GATE - 2017

G V V Sharma*

1. The rank of the matrix
$$\begin{bmatrix} 1 & -1 & 0 & 0 & 0 \\ 0 & 0 & 1 & -1 & 0 \\ 0 & 1 & -1 & 0 & 0 \\ -1 & 0 & 0 & 0 & 1 \\ 0 & 0 & 0 & 1 & -1 \end{bmatrix}$$
is.....
2. The general solution of the differential equation
$$\frac{d^2y}{dx^2} + 2\frac{dy}{dx} - 5y = 0 \tag{2.1}$$
in terms of arbitrary constants K_1 and K_2 is
   a) $K_1e^{(-1+\sqrt{6})x} + K_2e^{(-1-\sqrt{6})x}$
   b) $K_1e^{(-1+\sqrt{8})x} + K_2e^{(-1-\sqrt{8})x}$
   c) $K_1e^{(-2+\sqrt{6})x} + K_2e^{(-2-\sqrt{6})x}$
   d) $K_1e^{(-2+\sqrt{8})x} + K_2e^{(-2-\sqrt{8})x}$
3. The smaller angle (in degrees) between the plane
$$x + y + z = 1 \tag{3.1}$$
$$2x - y + 2z = 0 \tag{3.2}$$
is .....
4. The residues of a function
$$f(z) = \frac{1}{(z-4)(z+1)^3}$$
are
   a) $\frac{-1}{27}$ and $\frac{-1}{125}$
   b) $\frac{1}{125}$ and $\frac{-1}{125}$
   c) $\frac{-1}{27}$ and $\frac{1}{5}$
   d) $\frac{1}{125}$ and $\frac{-1}{5}$
5.

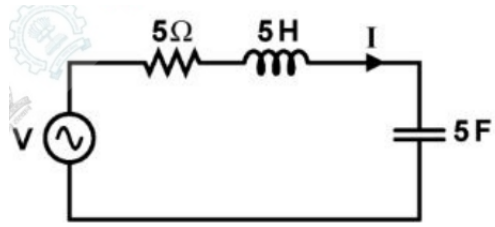

In the circuit shown, V is a sinusoidal voltage source. The current I is in phase with voltage V. The ratio $\frac{amplitude of voltage across the capacitor}{amplitude of voltage across the resistor}$ is.....

6. A connection is made consisting of resistance A in series with a parallel combination of resistances B and C. Three resistors of value 10 Ω, 5Ω, 2Ω are provided. Consider all possible permutations of the given resistors into the position A, B, C, and identity the configuration with maximum possible overall resistance, and also the ones with minimum possible overall resistance. The ratio of maximum to minimum values of the resistance (up to second decimal place) is .....
7. An LTI system with unit sample response
$$h[n] = 5\delta[n] - 7\delta[n-1] + 7\delta[n-3] - 5\delta[n-4]$$
is a
   a) low-pass filter
   b) high-pass filter
   c) band-pass filter
   d) band-stop filter
8. The input x(t) and the output y(t) of a continuous-time system are related as
$$y(t) = \int_{t-T}^{t} x(u)du \tag{8.1}$$
The system is
   a) linear and time-variant
   b) linear and time-invariant
   c) non-linear and time-variant
   d) non-linear and time-invariant
9. An n-channel enhancement mode MOSFET is biased at $V_{GS} > V_{TH}$ and $V_{DS} > (V_{GS} - V_{TH})$, where V_{GS} is the gate-to-source voltage, V_{DS} is the drain to source voltage and V_{TH} is the threshold voltage. Considering channel length modulation effect to be significant, the MOS-

*The author is with the Department of Electrical Engineering, Indian Institute of Technology, Hyderabad 502285 India e-mail: gadepall@iith.ac.in. All content in this manual is released under GNU GPL. Free and open source.

FET behaves as a

a) voltage source with zero output impedance
b) voltage source with non-zero output impedance
c) current source with finite output impedance
d) current source with infinite output impedance

10. An *npn* bipolar junction (BJT) is operating in the active region. If the reverse bias across the base-collector junction is increased,then
    a) the effective base width increases and common-emitter current gain increases
    b) the effective base width increases and common-emitter current gain decreases
    c) the effective base width decreases and common-emitter current gain increases
    d) the effective base width decreases and common-emitter current gain decreases
11. Consider an n-channel MOSFET having width W, length L, electron mobility in the channel μ_n and oxide capacitance per unit area C_{OX}. If gate-to-source voltage $V_{GS} = 0.7V$, drain-to-source voltage $V_{DS} = 0.1V$, $\mu_n C_{OX} = 100\frac{\mu A}{V^2}$, threshold voltage $V_{TH} = 0.3V$ and $\frac{W}{L} = 50$, then the trasconductance g_m (in mA/V) is.....
12.

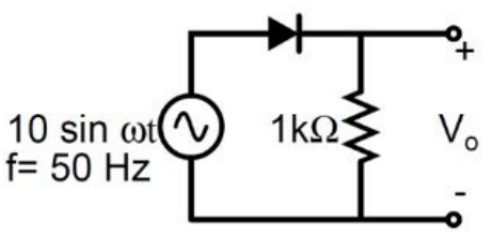

The output V_o of the diode circuit shown in the figure is connected to an averaging DC voltmeter. The reading on the DC voltmeter in volts, neglecting the voltage drop across the diode, is .....

13.

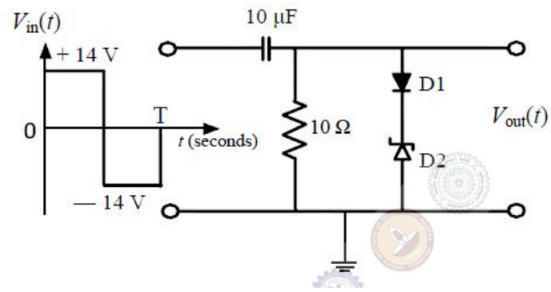

In the figure, D1 is a real silicon *pn* junction diode with a drop of $0.7V$ under forward bias condition and D2 is a Zener diode with breakdown voltage of $-6.8V$. The input $V_{in}(t)$ is a periodic square wave of period T, whose one period is shown in the figure.

Assuming $10\tau << T$, where τ is the time constant of the circuit, the maximum and minimum values of the output waveform are respectively.

a) 7.5V and -20.5V
b) 6.1V and -21.9V
c) 7.5V and -21.2V
d) 6.1V and -22.6V

14.

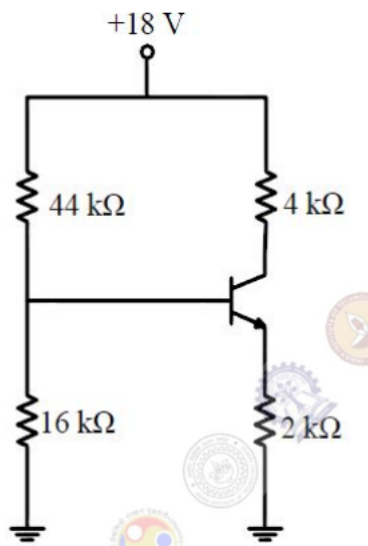

Consider the circuit shown in the figure. Assume base-to-emitter voltage $V_{BE} = 0.8$ V and common-base current gain (α) of the transistor is unity

The value of the collector-to-emitter voltage V_{CE} (in volt) is .....

15.

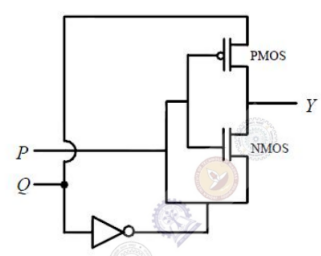

For the circuit shown in the figure, P and Q are the inputs and Y is the output.

The logic implemented by the circuit is

a) XNOR

b) XOR
c) NOR
d) OR

16.

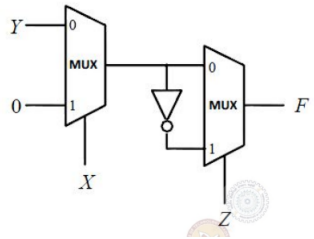

Consider the circuit shown in the figure.

The Boolean expression F implemented by the circuit is

a) $\overline{XYZ} + XY + \overline{Y}Z$
b) $\overline{X}Y\overline{Z} + XZ + \overline{Y}Z$
c) $\overline{X}Y\overline{Z} + XY + \overline{Y}Z$
d) $\overline{XYZ} + XZ + \overline{Y}Z$

17. In a DRAM,

a) periodic refreshing is not required
b) information is stored in a capacitor
c) information is stored in a latch
d) both read and write operations can be performed simultaneously

18.

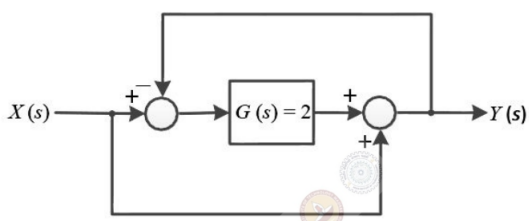

For the system shown in the figure, $\frac{Y(s)}{X(s)}$ =.....

19. Consider the state realization

$$\begin{bmatrix} x_1(t) \\ x_2(t) \end{bmatrix} = \begin{bmatrix} 0 & 0 \\ 0 & -9 \end{bmatrix} \begin{bmatrix} x_1(t) \\ x_2(t) \end{bmatrix} + \begin{bmatrix} 0 \\ 45 \end{bmatrix} u(t),$$

with the initial condition

$$\begin{bmatrix} x_1(0) \\ x_2(0) \end{bmatrix} = \begin{bmatrix} 0 \\ 0, \end{bmatrix}$$

where u(t) denotes the unit step function. The value of

$$\lim_{t \to \infty} |\sqrt{x_1^2(t) + x_2^2(t)}| =$$

20. Which of the following statements is incorrect?

a) Lead compensator is used to reduce the settling time.
b) Lag compensator is used to reduce the steady state error.
c) Lead compensator may increase the order of a system.
d) Lag compensator always stabilizes an unstable system.

21.

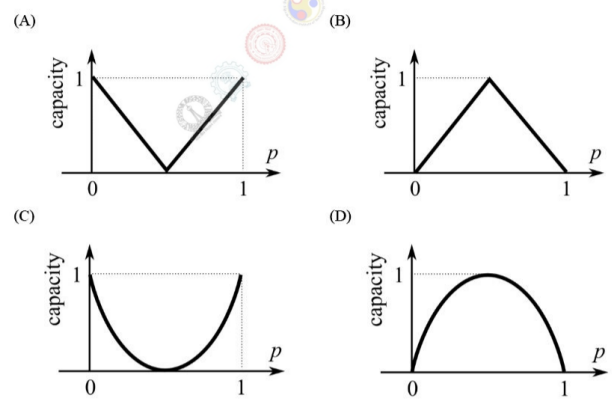

Which of the following graphs shows the Shannon capacity (channel capacity) in bits of a memoryless binary symmetric channel with crossover probability p?

22. Consider the random process

$$X(t) = U + Vt,$$

where U is a zero-mean Gaussian random variable and V is a random variable uniformly distributed between 0 and 2. Assume that U and V are statistically independent. The mean value of the random process at t = 2 is .....

23. A sinusoidal message signal is converted to a PCM signal using a uniform quantizer. The required signal-to-quantization noise ratio (SQNR) at the output of the quantizer is 40 dB. The minimum number of bits per sample needed to achieve the desired SQNR is .....

24.

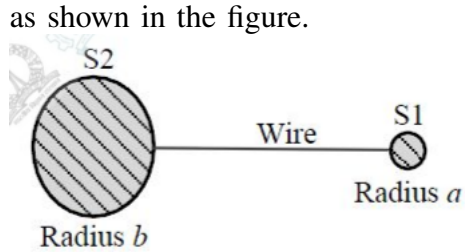

Two conducting spheres S_1 and S_2 of radii a and $(b > a)$ respectively, are placed far apart and connected by a long, thin conducting wire, as shown in the figure.

For some charge placed on this structure, the potential and surface electric field on S_1 are V_a and E_a, and that on S_2 are V_b and E_b, respectively. Then, which of the following is CORRECT?

a) $V_a = V_b$ and $E_a < E_b$
b) $V_a > V_b$ and $E_a > E_b$
c) $V_a = V_b$ and $E_a > E_b$
d) $V_a > V_b$ and $E_a = E_b$

25. A two-wire transmission line terminates in a television set. The VSWR measured on the line is 5.8. The percentage of power that is reflected from the television set is.....

26. The values of the integrals

$$\int_0^1 \left(\int_0^1 \frac{x-y}{(x+y)^3} dy \right) dx$$

and

$$\int_0^1 \left(\int_0^1 \frac{x-y}{(x+y)^3} dx \right) dy$$

are

a) same and equal to 0.5
b) same and equal to -0.5
c) 0.5 and -0.5, respectively
d) -0.5 and 0.5, respectively

27. An integral I over a counter-clockwise circle C is given by

$$\int_C \frac{z^2-1}{z^2+1} e^z dz$$

If C is defined as $|z| = 3$, then the value of I is

a) $\pi i \sin(1)$
b) $-2\pi i \sin(1)$
c) $-3\pi i \sin(1)$
d) $-4\pi i \sin(1)$

28. If the vector function

$$\vec{F} = \hat{a}_x(3y - k_1 z) + \hat{a}_y(k_2 x - 2z) - \hat{a}_z(k_3 y + z)$$

is irrotational, then the values of the constants k_1, k_2 and k_3, respectively, are

a) 0.3, -2.5, 0.5
b) 0.0, 3.0, 2.0
c) 0.3, 0.33, 0.5
d) 4.0, 3.0, 2.0

29. Passengers try repeatedly to get a seat reservation in any train running two stations until they are successful. If there is 40% chance of getting reservation in any attempt by a passenger, then the average number of attempts that passengers need to make to get a seat reserved is .....

30. The minimum value of the function

$$f(x) = \frac{1}{3} x(x^2 - 3)$$

in the interval $-100 \leq x \leq 100$ occurs at x = ...

31.

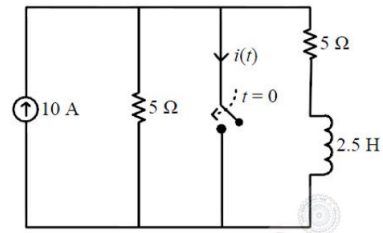

The switch in the circuit, shown in the figure, was open for a long time and is closed at t = 0.

The current $i(t)$ (in ampere) at t = 0.5 seconds is .....

32.

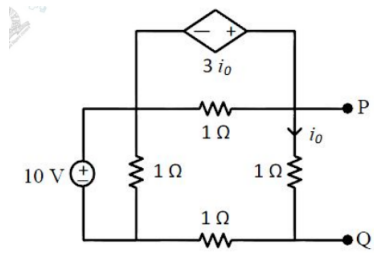

Consider the circuit shown in the figure.

The Thevenin equivalent resistance (in Ω) across P-Q is .....

33. Consider an LTI system with magnitude response

$$|H(f)| = \left\{ \begin{array}{l} 1 - \frac{|f|}{20}, |f| \leq 20 \\ 0, |f| > 20 \end{array} \right\}$$

If the input to the system is

$$x(t) = 8\cos(20\pi t + \frac{\pi}{4} + 16\sin(40\pi t + \frac{\pi}{8} + 24\cos(80\pi t + \frac{\pi}{16}$$

then the average power of the output signal $y(t)$ is .....

34. The transfer function of a causal LTI system is $H(s) = \frac{1}{s}$. If the input to the system is

$$x(t) = [\frac{\sin(t)}{\pi t}]u(t),$$

where $u(t)$ is a unit step function, the system output $y(t)$ as $t \to \infty$ is.....

35.

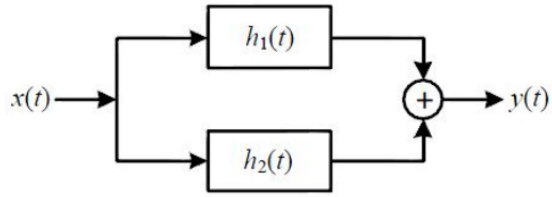

Consider the parallel combination of two LTI systems shown in the figure.

The impulse responses of the systems are

$$h_1(t) = 2\delta(t+2) - 3\delta(t+1)$$

$$h_2(t) = \delta(t-2).$$

If the input $x(t)$ is a unit step signal, then the energy of $y(t)$ is.....

36. A MOS capacitor is fabricated on p-type Si(Silicin) where the metal work funtion is 4.1eV and electron affinity of Si is 4.0eV. $E_C - E_F = 0.9eV$, where E_C and E_F are the conduction band minimum and the Fermi energy levels of Si, respectively. Oxide $\epsilon_r = 3.9$, $\epsilon_o = 8.85 \times 10^{-14} F/cm$ oxide thickness $t_{ox} = 0.1\mu m$ and electronic charge $q = 1.6 \times 10^{-19} C$. If the measured flat band voltage of this capacitor is -1 V, then the magnitude of the fixed charge at the oxide-semiconductor interface, in nC/cm^2,is .....
37. For a particular intensity of incident light on a silicon *pn* junction solar cell, the photocurrent density (J_L) is 2.5 $\frac{mA}{cm^2}$ and the open-circuit voltage V_{oc} is 0.451 V. Consider thermal voltage (V_T to be 25 mV. If the intensity of the incident light is increased by 20 times, assuming that the temperature remains unchanged, V_{oc} (in volts) will be.....
38. Two n-channel MOSFETs, T_1 and T_2, are identical in all respects except that the width of T_2 is double that of T_1. Both the transistors are biased in the saturation region of operation, but the gate overdrive voltage ($V_{GS} - V_{TH}$) of T_2 is double that of T_1, where V_{GS} and V_{TH} are the gate-to-source voltage and threshold voltage of the transistors, respectively. If the drain current and transconductance of T_1 are I_{D1} and g_{m1} respectively, the corresponding values of these two parameters for T_2 are
    a) $8I_{D1}$ and $2g_{m1}$
    b) $8I_{D1}$ and $4g_{m1}$
    c) $4I_{D1}$ and $4g_{m1}$
    d) $4I_{D1}$ and $2g_{m1}$
39.

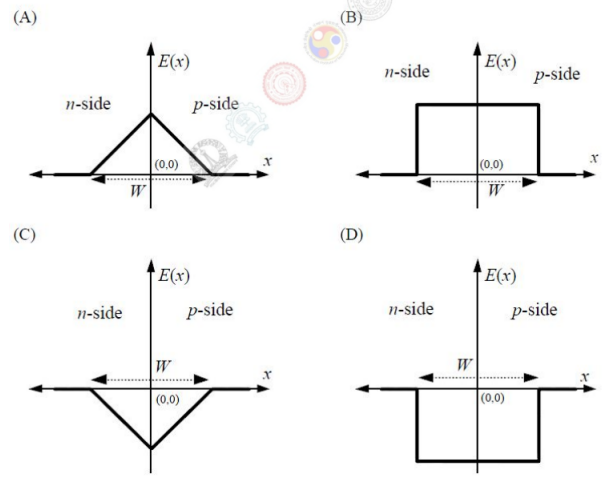

An abrupt pn junction (located at x = 0) is uniformly doped on both p and n sides. The width of the depletion region is W and the electric field variation in the x-direction is E(X). Which of the following figures represents the electric field profile near the pn junction?

40.

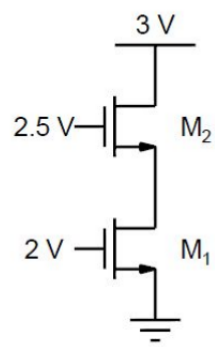

Assuming that transistors M_1 and M_2 are identified and have a threshold voltage of 1 V, the state of transistors M_1 and M_2 are respectively

    a) Saturation, Saturation
    b) Linear, Linear
    c) Linear, Saturation
    d) Saturation, Linear
41. A unity feedback control system is characterized by the open-loop transfer function

$$G(s) = \frac{2(s+1)}{s^3 + ks^2 + 2s + 1}$$

The value of k for which the system oscillates at 2 rad/s is.....

42.

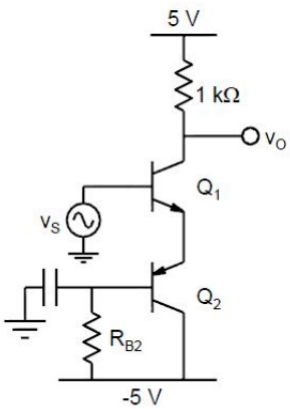

In the circuit shown, transistors Q_1 and Q_2 are biased at a collector current of 2.6 mA. Assuming that transistor current gains are sufficiently large to assume collector equal to emitter current and thermal voltage of 2.6 mV, the magnitude of voltage gain $\frac{V_o}{V_s}$ in the mid-band frequency range is .....(up to second decimal place).

43.

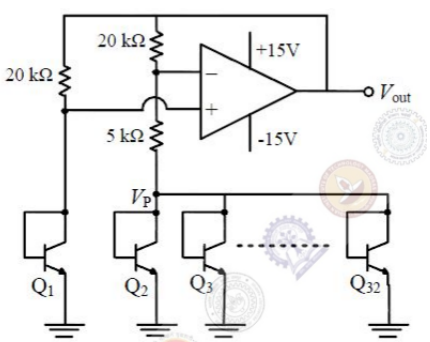

In the voltage reference circuit shown in the figure, the op-amp is ideal and the transistors Q_1, Q_2,.....,Q_{32} are identical in all respects and have infinitely large values of common-emitter current gain β). The collector current (I_c) of the transistors is related to their base-emitter voltage (V_{BE}) by the relation $I_c = I_S exp(V_{BE}/V_T)$, where ($I_s$) is the saturation current. Assume that the voltage (V_p) shown in the figure is 0.7 V and the thermal voltage (V_p) = 26 mV.

The output voltage V_{out}(in volts) is .....

44.

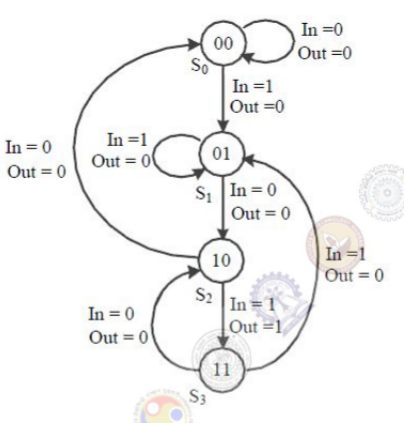

The state diagram of a finite state machine (FSM) designed to detect an overlapping sequence of three bits is shown in the figure. The FSM has an input $'In'$ and an output $'Out'$. The initial state of the FSM is S_o.

If the input sequence is 10101101001101, starting with the left-most bit, then the number of times $'Out'$ will be 1 is .....

45.

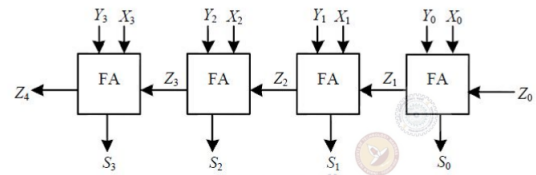

Figure I

Figure I shows a 4-bit ripple carry adder realized using full address and Figure II shows the circuit of a full-adder (FA). The propagation delay of the XOR, AND and OR gate in Figure II are 20ns, 15ns, and 10ns, respectively. Assume all the inputs to the 4-bit adder are initially reset to 0.

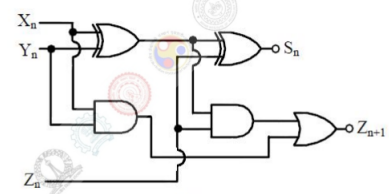

Figure II

At t=0, the inputs to the 4-bit adder are changed to $X_3X_2X_1X_0$ = 1100, $Y_3Y_2Y_1Y_0$ = 0100 and Z_O = 1. The output of the ripple carry will be stable at t (in ns) =.....

46.

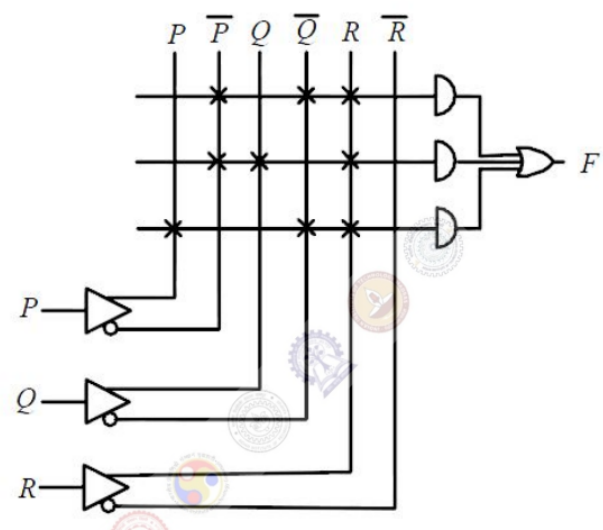

A programmable logic array (PLA) is shown in the figure.

The Boolean function F implemented is

a) $\overline{P}\,\overline{Q}$ R + $\overline{P}$ Q R + P $\overline{Q}\,\overline{R}$

b) ($\overline{P}$ + $\overline{Q}$ + R) ($\overline{P}$ + Q + R) (P + $\overline{Q}$ + $\overline{R}$)

c) $\overline{P}\,\overline{Q}$ R + $\overline{P}$ Q R + P $\overline{Q}$ R

d) ($\overline{P}$ + $\overline{Q}$ + R) ($\overline{P}$ + Q + R) (P + $\overline{Q}$ + R)

47. A second-ordered LTI system is described by the following state equations.

$$\frac{d}{dt}x_1(t) - x_2(t) = 0 \qquad (47.1)$$

$$\frac{d}{dt}x_2(t) + 2x_1(t) + 3x_2(t) = r(t) \qquad (47.2)$$

where x_1 t and x_2 t are two state variables and r(t) denotes the input. The output c(t)=x_1 (t). The system is

a) undamped (oscillatory)
b) underdamped
c) critically damped
d) overdamped

48.

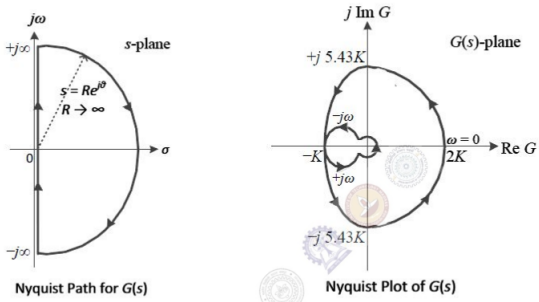

A unity feedback control system is characterized by the open-loop transfer function

$$G(s) = \frac{10k(s+2)}{s^3 + 3s^2 + 10}$$

The Nyquist path and the corresponding Nyquist plot of G(s) are shown in the figures below.

If $0 < k < 1$, then the number of poles of the closed-loop transfer function that lie in the right half of the s-plane is

a) 0
b) 1
c) 2
d) 3

49. The signal $x(t) = \sin(14000\pi t)$, where t is in seconds, is sampled at a rate of 9000 samples per second. The sampled signal is the input to an ideal lowpass filter with frequency response $H(f)$ as follows:

$$H(f) = \left\{ \begin{array}{l} 1, |f| \leq 12kHz \\ 0, |f| > 12kHz \end{array} \right\}$$

What is the number of sinusoids in the output and their frequencies in kHz?

a) Number = 1, frequency = 7
b) Number = 3, frequencies = 2, 7, 11
c) Number = 2, frequencies = 2, 7
d) Number = 2, frequencies = 7, 11

50. The unmodulated carrier power in an AM tranmitter is 5 kW. This carrier is modulated by a sinusoidal modulating signal. The maximum percentage of modulation is 50%. If it is reduced to 40%, then the maximum unmodulated carrier power(in kW) that can be used without overloading the transmitter is .....

51. A modulating signal given by

$$x(t) = 5\sin(4\pi 10^3 t - 10\pi \cos 2\pi 10^3 t)V$$

is fed to a phase modulator with phase deviation constant $k_p = 5rad/V$. If the carrier frequency is 20 kHz, the instantaneous frequency (in kHz) at t = 0.5ms is .....

52.

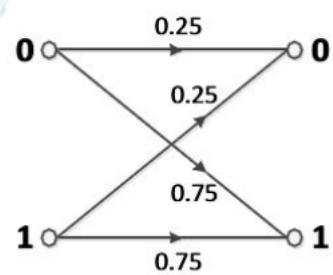

Consider a binary memoryless channel characterized by the transition probability diagram shown in the figure.

The channel is

a) lossless
b) noiseless
c) useless
d) deterministic

53. An electron q_1 is moving in free space with velocity 10^5 m/s towards a stationary electron q_2 far away. The closest distance that this moving electron gets to the stationary electron before the repulsive force diverts it path is .....$\times 10^{-8}$m. [Given, mass of electron $m = 9.11 \times 10^{-31}$kg, charge of electron $e = -1.6 \times 10^{-19}$C, and permittivity $\epsilon_o = 1/36\pi \times 10^{-9} F/m$

54. Standard air-filled rectangular waveguides of dimensions a = 2.29 cm and b = 1.02 cm are designed for radar applications. It is desired that these waveguides operate only in the dominant TE_{10} mode with the operating frequency at least 25% above the cutoff frequency of the

TE_{10} mode but not higher than 95% of the next higher cutoff frequency. The range of the allowable operating frequency f is .....

a) $8.19GHz \leq f \leq 13.1GHz$
b) $8.19GHz \leq f \leq 12.45GHz$
c) $6.55GHz \leq f \leq 13.1GHz$
d) $1.64GHz \leq f \leq 10.24GHz$

55.

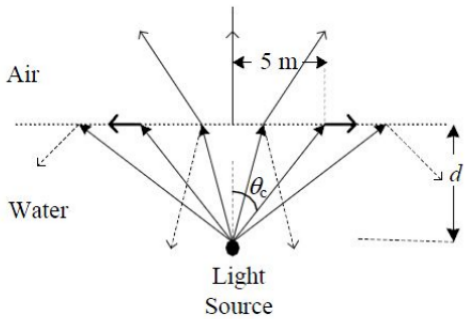

The permittivity of water at optical frequencies is 1.75 ϵ_0. It is found that an isotropic light source at a distance d under water forms an illuminated circular area of radius 5 m, as shown in the figure. The critical angle is θ_c.

The value of d (in meter) is .....

56. The ninth and the tenth of this month are Monday and Tuesday.....

a) figuratively
b) retrospectively
c) respectively
d) rightfully

57. It is.....to read this year's textbook ..... the last year's.

a) easier, than
b) most easy, than
c) easier, from
d) easier, from

58. A rule states that in order to drink beer, one must be over 18 years old. In a bar, there are 4 people, P is 16 years old, Q is 25 years old, R is drinking milkshake and S is drinking a beer. What must be checked to ensure that the rule is being followed ?

a) Only P's drink
b) Only P's drink and S's age
c) Only S's drink
d) Only P's drink, Q's drink and S's age

59. Fatima starts from point P, goes North for 3 km, and the East for 4 km to reach point Q. She then turns to face point P and goes 15 km in that direction. She then goes North for 6 km. How far is she from point P, and in which direction should she go to reach point P?

a) 8 km, East
b) 12 km, North
c) 6 km, East
d) 10 km, North

60. 500 students are taking one or more courses out of Chemistry, Physics, and Mathematics. Registration records indicate course enrolment as follows: Chemistry (329), Physics (186), Mathematics (295), Chemistry and Physics (83), Chemistry and Mathematics (217), and Physics and Mathematics (63). How many students are taking all 3 subjects ?

a) 37
b) 43
c) 47
d) 53

61. "If you are looking for a history of India, or for an account of the rise and fall of the British Raj, or for the reason of the cleaving of the subcontinent into two mutually antagonistic parts and the effects this mutilation will have in the respective sections, and ultimately on Asia, you will not find it in these pages; for though I have spent a lifetime in the country. I lived too near the seat of events , and was too intimately associated with the actors, to get the perspective needed for the impartial recording of these matters."
Which of the following statements best reflects the author's opinion?

a) An intimate association does not allow for the necessary perspective.
b) Matters are recorded with an impartial perspective.
c) An intimate association offers an impartial perspective.
d) Actors are typically associated with the impartial recording of matters.

62. Each of P, Q, R, S, W, X, Y and Z has been married at most once. X and Y are married and have two children P and Q, z is the grandfather of the daughter S of P. Further, Z and W are married and are parents of R. Which one of the following must necessarily be FALSE?

a) X is the mother-in law of R
b) P and R are not married to each other

c) P is a son of X and Y
d) Q cannot be married to R

63. 1200 men and 500 women can build a bridge in 2 weeks. 900 men and 250 women will take 3 weeks to build the same bridge. How many men will be needed to build the bridge in one week?
a) 300
b) 3300
c) 3600
d) 3900

64. The number of 3-digit numbers such that the digit 1 is never to the immediate right of 2 is
a) 781
b) 791
c) 881
d) 891

65.

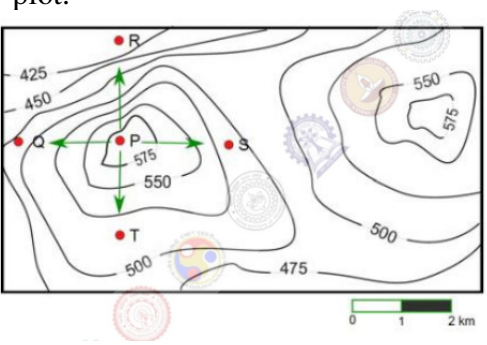

A contour line joins locations having the same height above the mean sea level. The following is a contour plot of a geographical region. Contour lines are shown at 25 m intervals in this plot.

a) P to Q
b) P to R
c) P to S
d) P to T