# Actividad_16

00303318

Ejercicio 1: Elimine los siguientes datos: 95-72-84-100-82

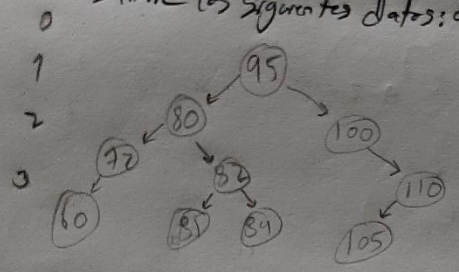


Eliminación del 95

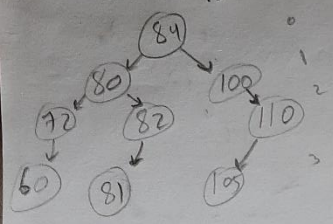


Eliminación del 100

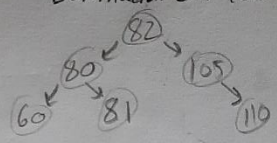


Eliminación del 82

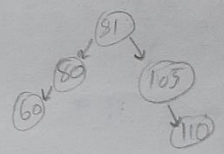


Eliminación del 72

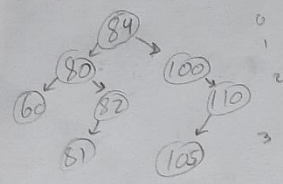


Eliminación del 84

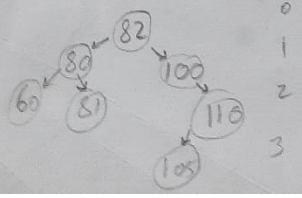

Ejercicio 2: Insertando los siguientes datos:

86-65-70-67-73-93-69-25-66-68-47-62-10-60

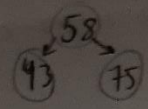


+ Insertando 86-65-70-67

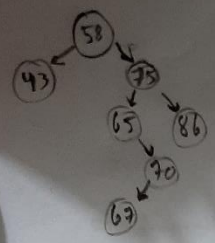


+ Insertando 66-68-47-62

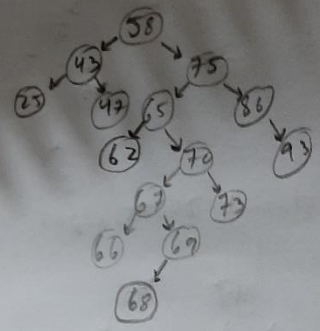


+ Insertando 73-93-69-25

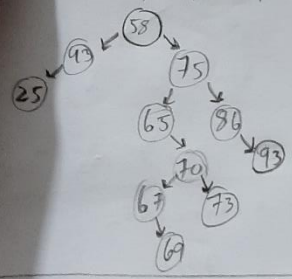


+ Insertando 10-60

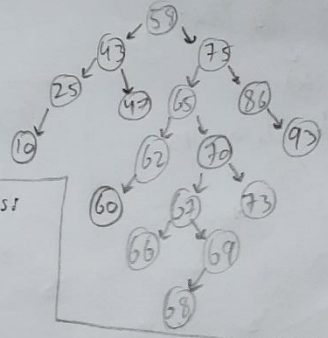

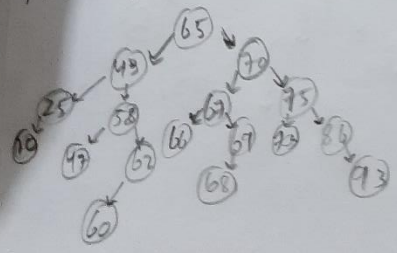

+ Orden despues de insertar datos:

Ejercicio 3: Elimine los siguientes datos:

25 - 75 - 66 - 65 - 62 - 10 - 43 - 47

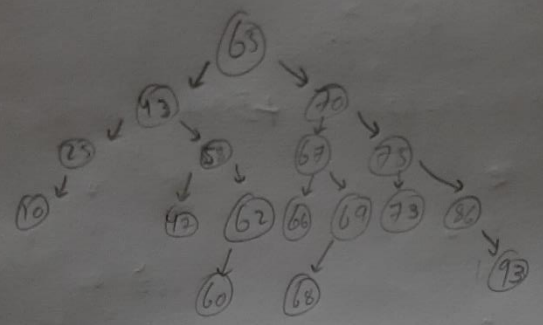


- Eliminando 25, 75, 66 y 65

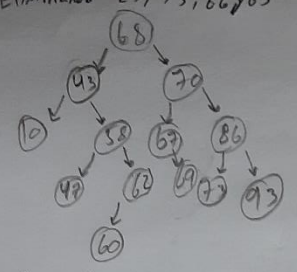


- Eliminando 47

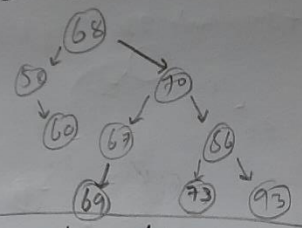


- Eliminando 62, 10 y 43

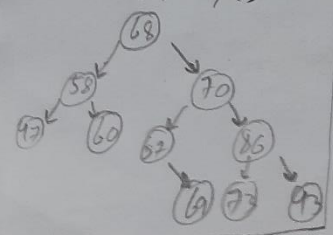

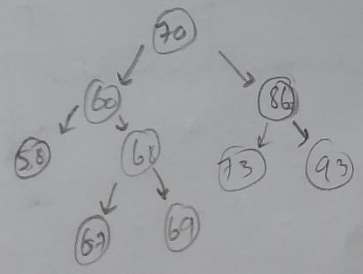

Después de eliminar datos: