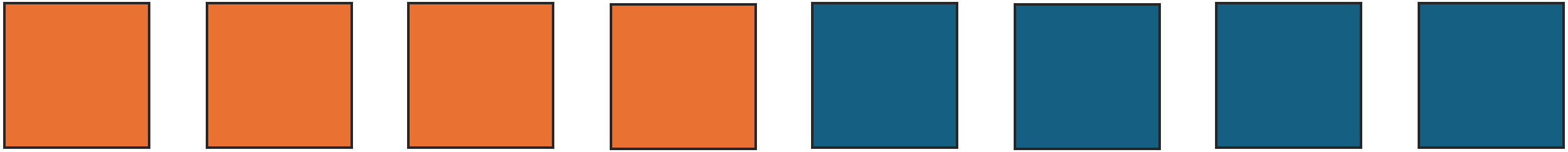

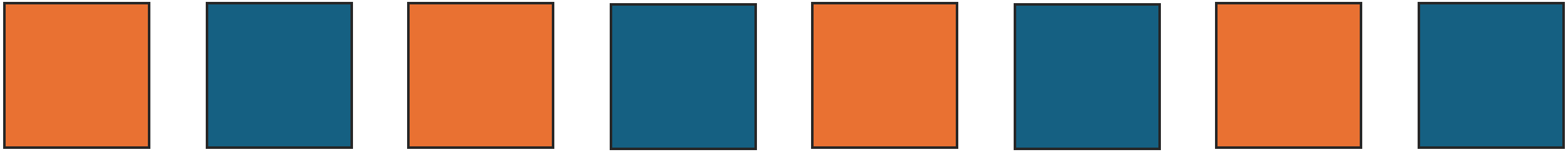

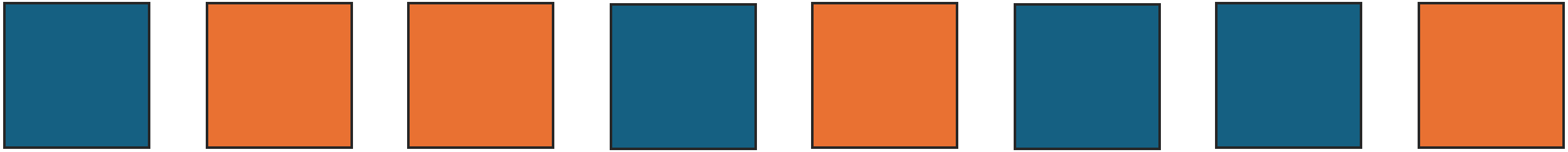

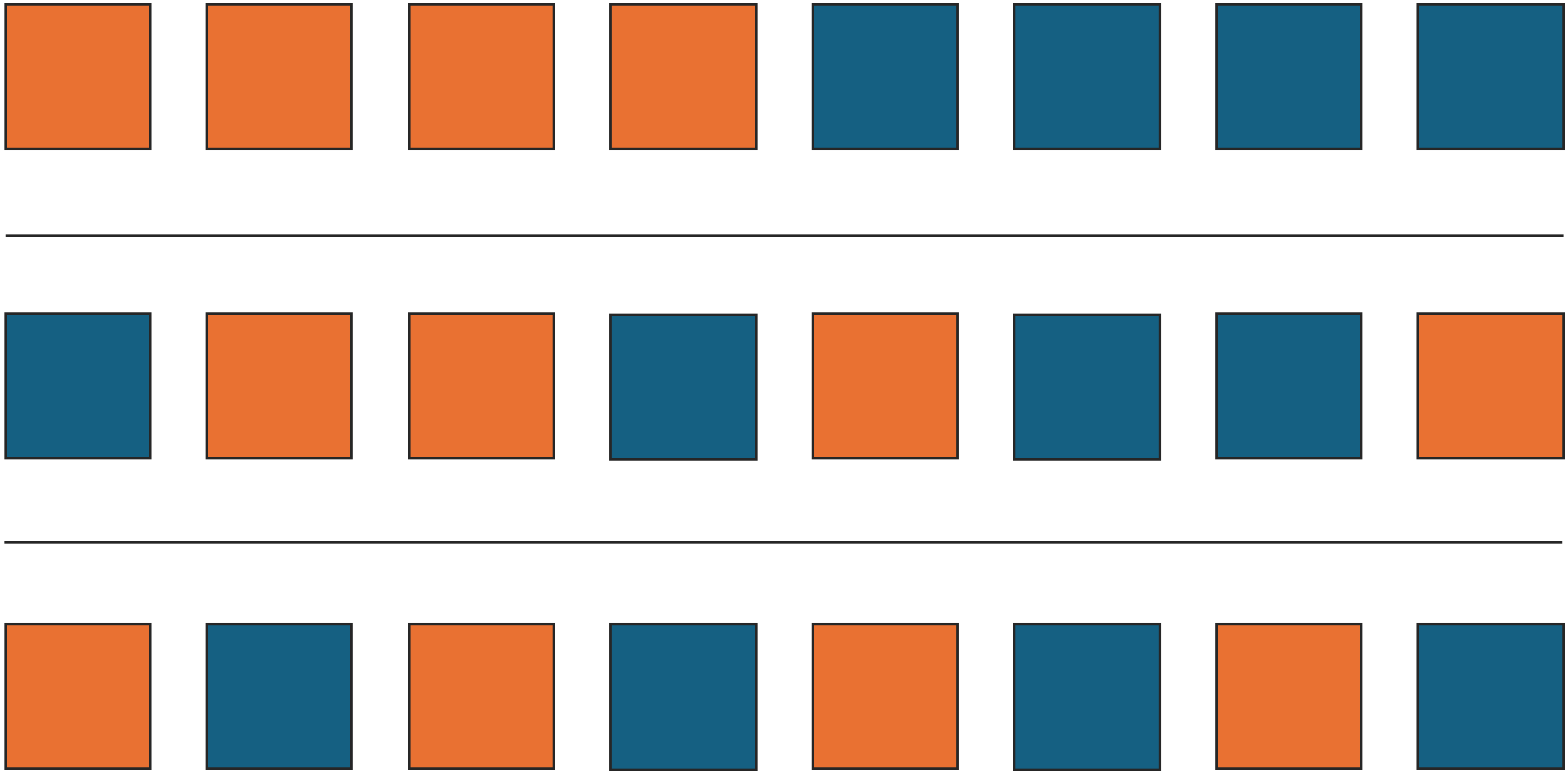

$\bar{y} = 15$

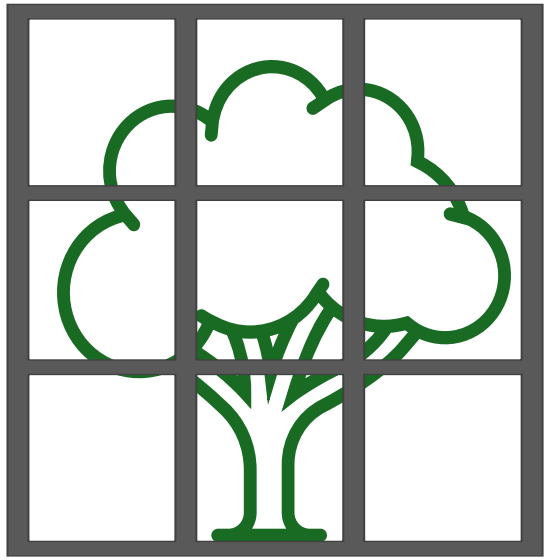

$\bar{y} = 5$

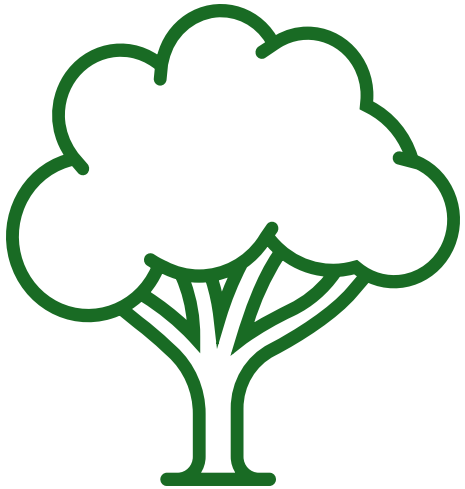

$\bar{y} = 15$

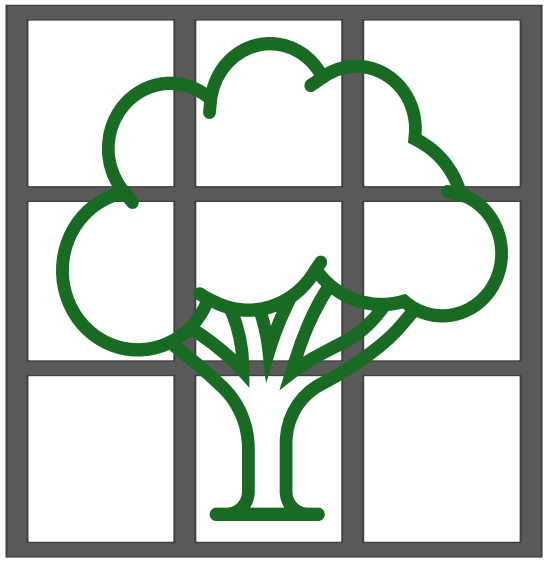

$\bar{y} = 13$

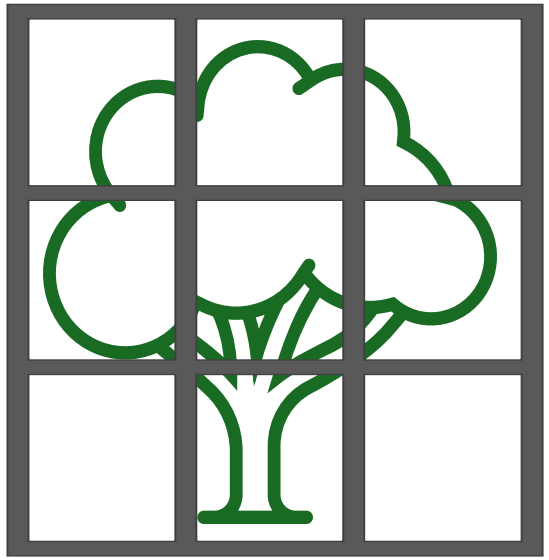

$\bar{y} = 2$

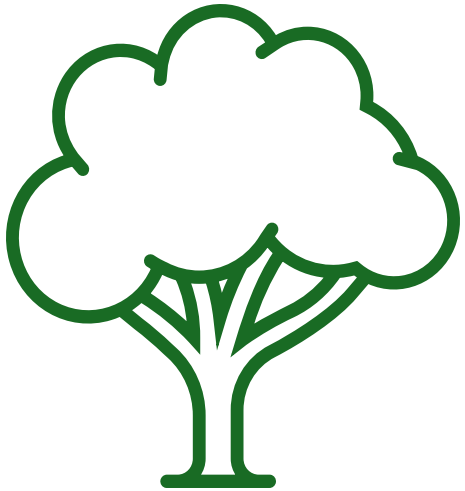

$\bar{y} = 6$

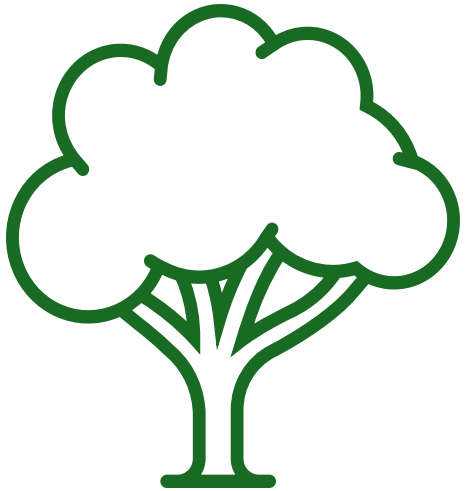

$\bar{y} = 17$

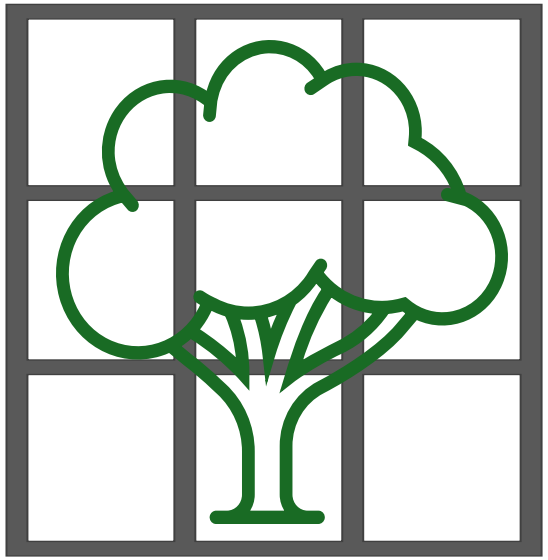

$\bar{y} = 16$

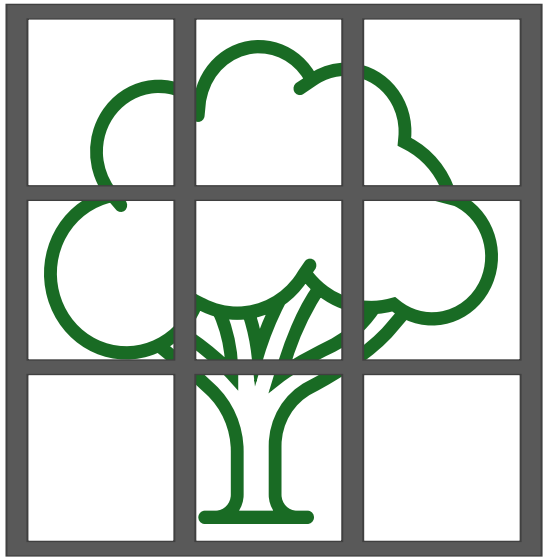

$\bar{y} = 4$

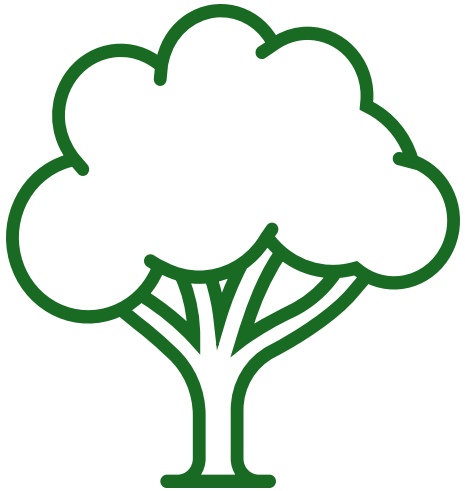

$\bar{y} = 7$

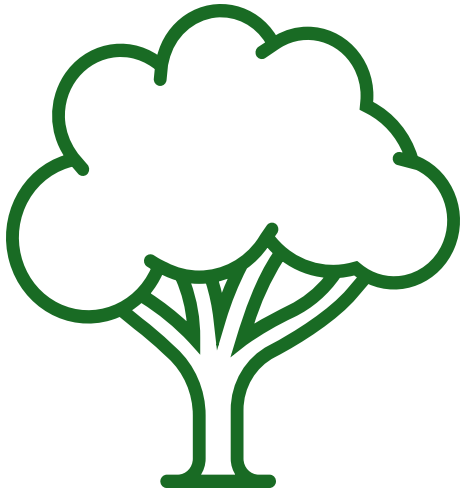

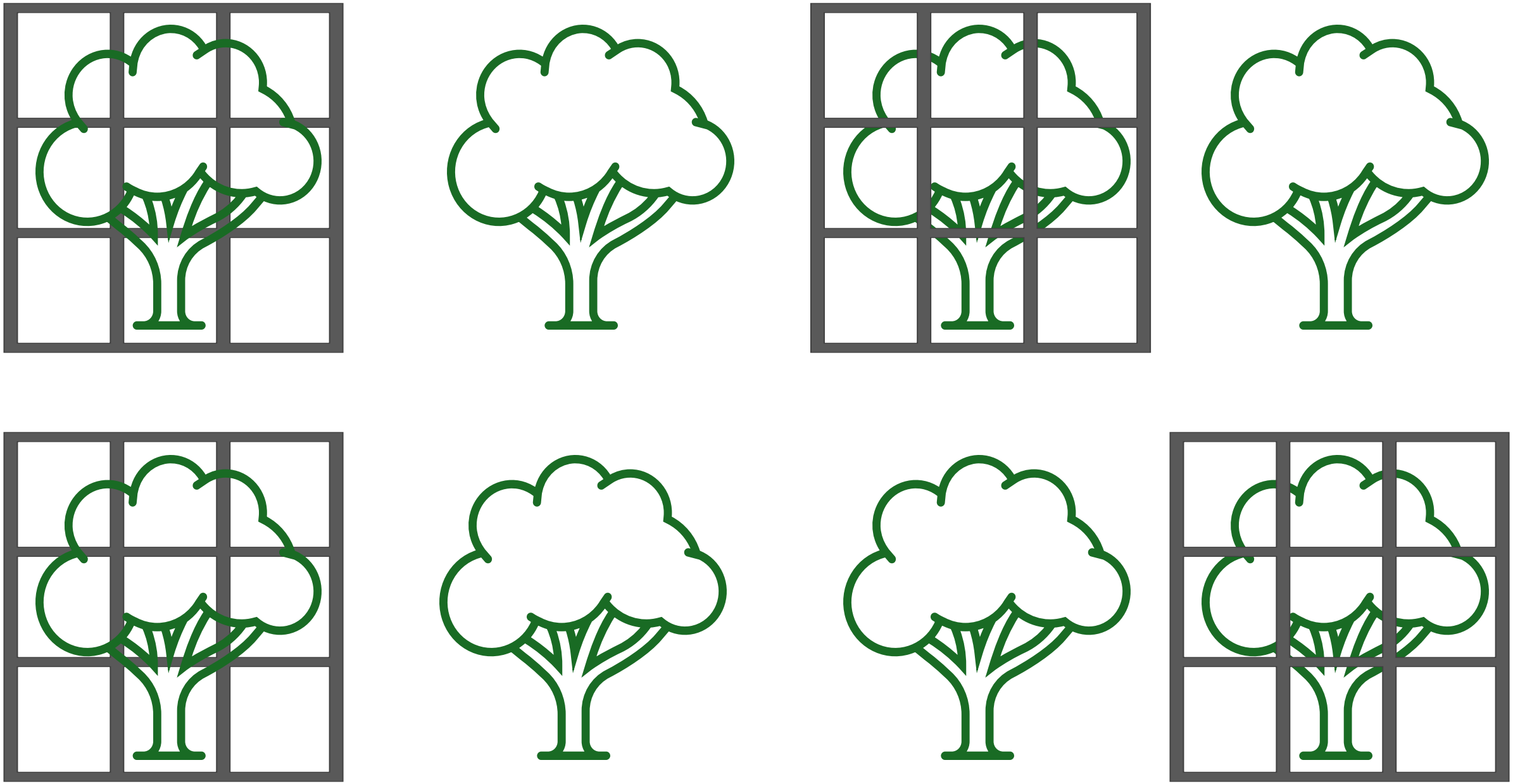

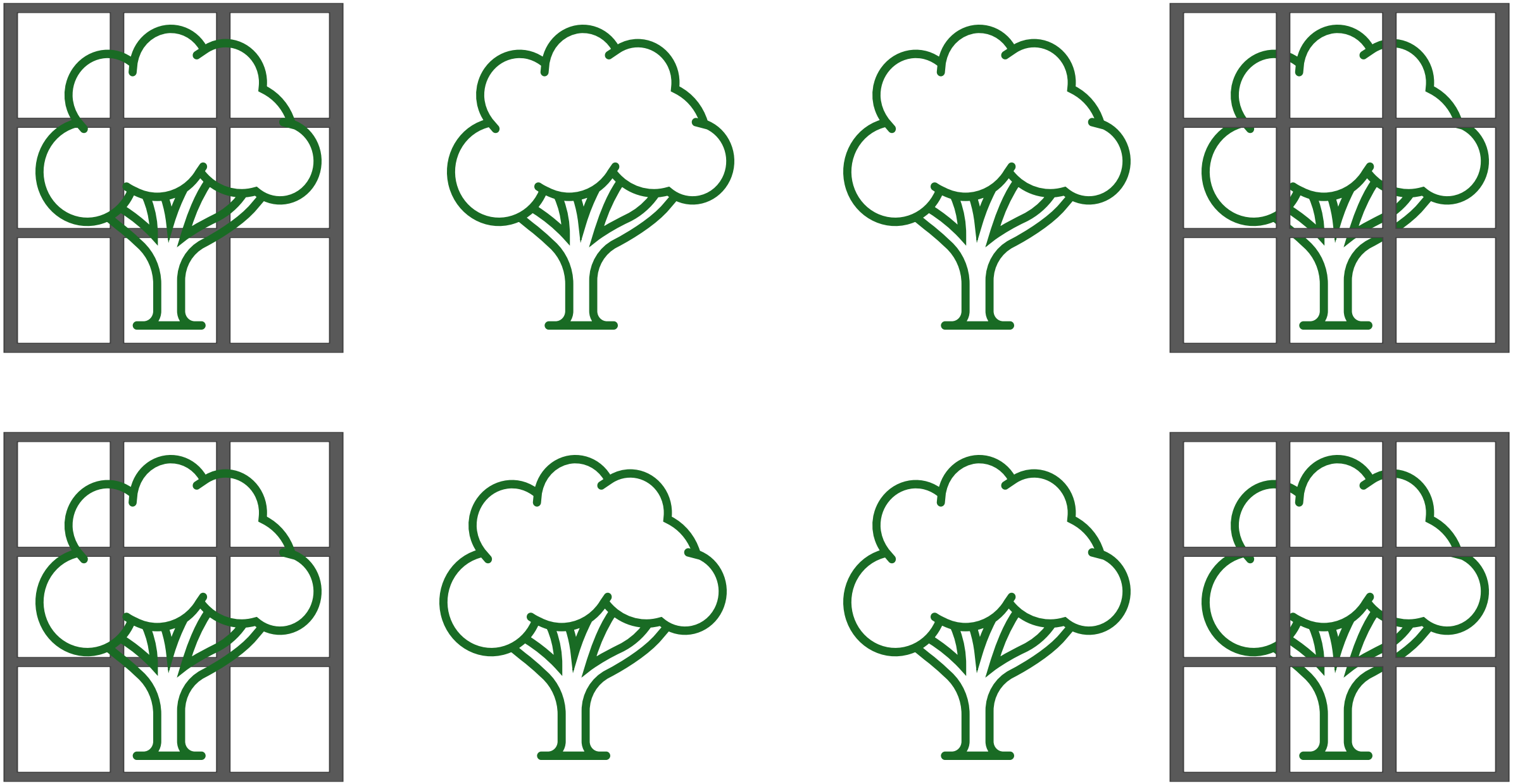

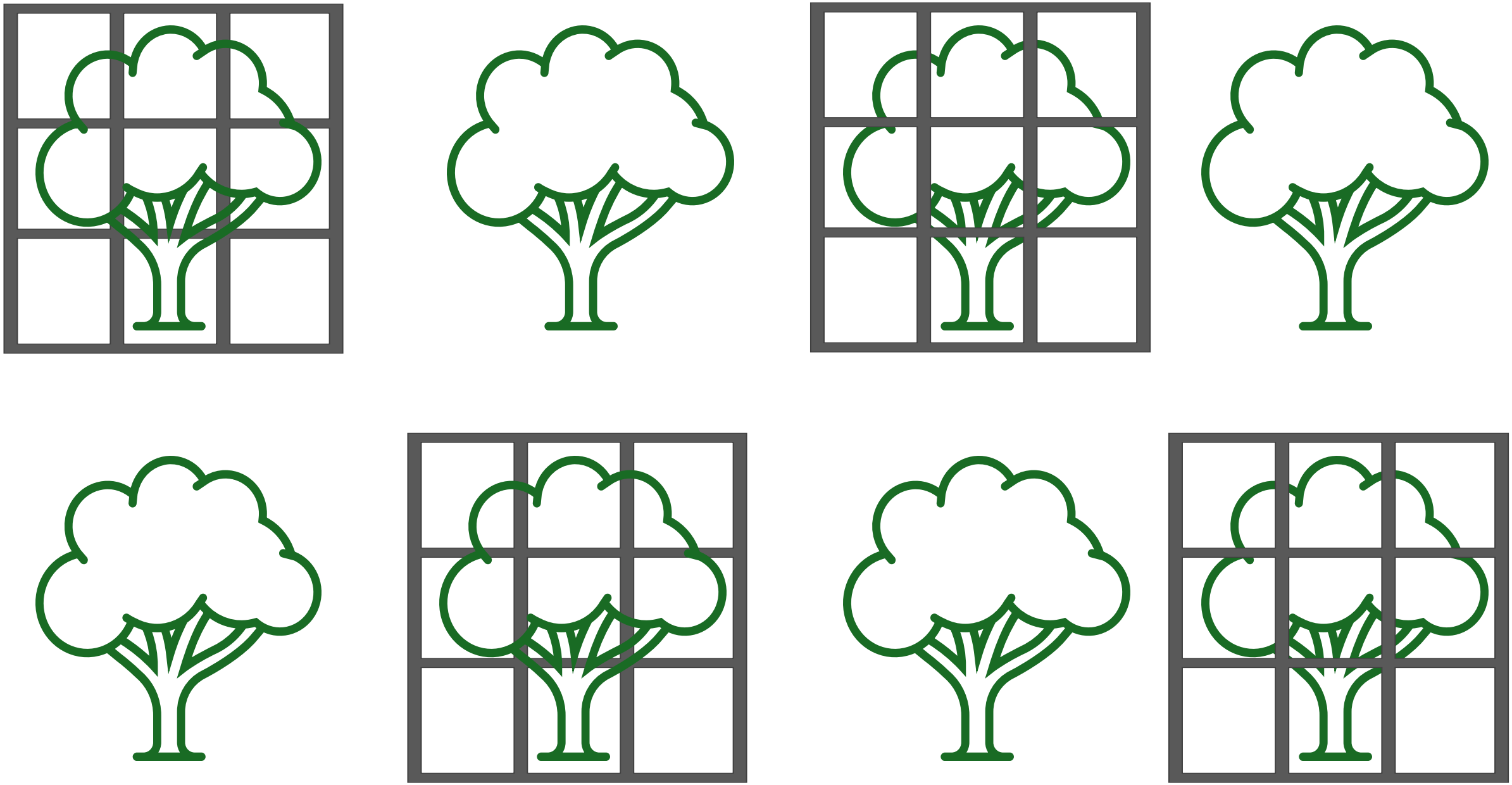