IT-314

LAB 4 : Class Diagram

Name : Sahil chaudhari

ID : 202201171

Q.1

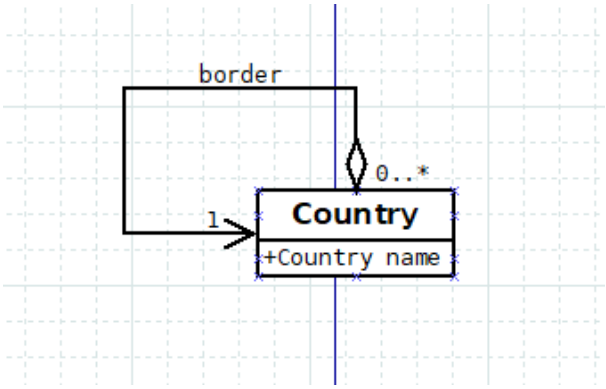

Prepare a class diagram for the following object diagram that shows a portion of Europe.

Q.2

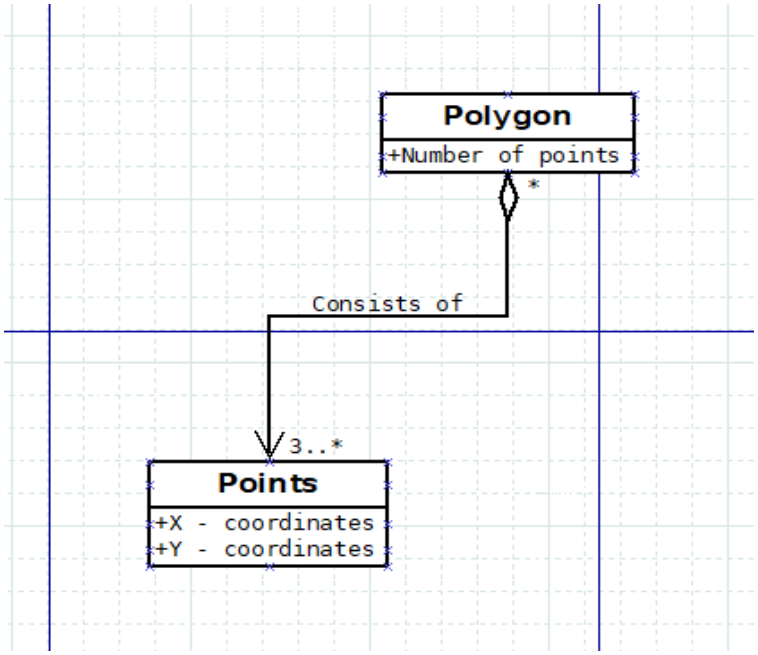

Prepare a class diagram for object diagram given in Figure -2. Explain your multiplicity decisions. What is the smallest number of points required to construct a polygon? Does it make a difference whether or not point may be shared between polygons? Your answer should address the fact that points are ordered.

Q.3

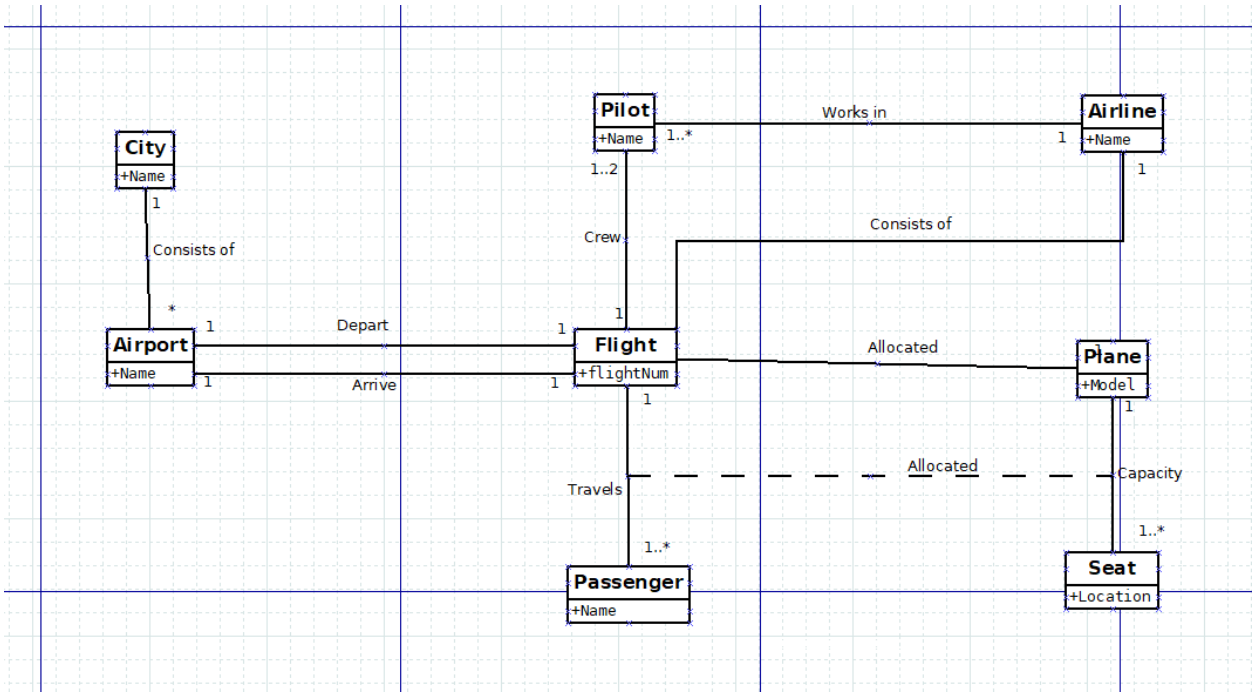

Figure 3 is a partially completed class diagram of an air transportation system. Add multiplicities in the diagram. Also add association names to unlevelled associations.

Q.4

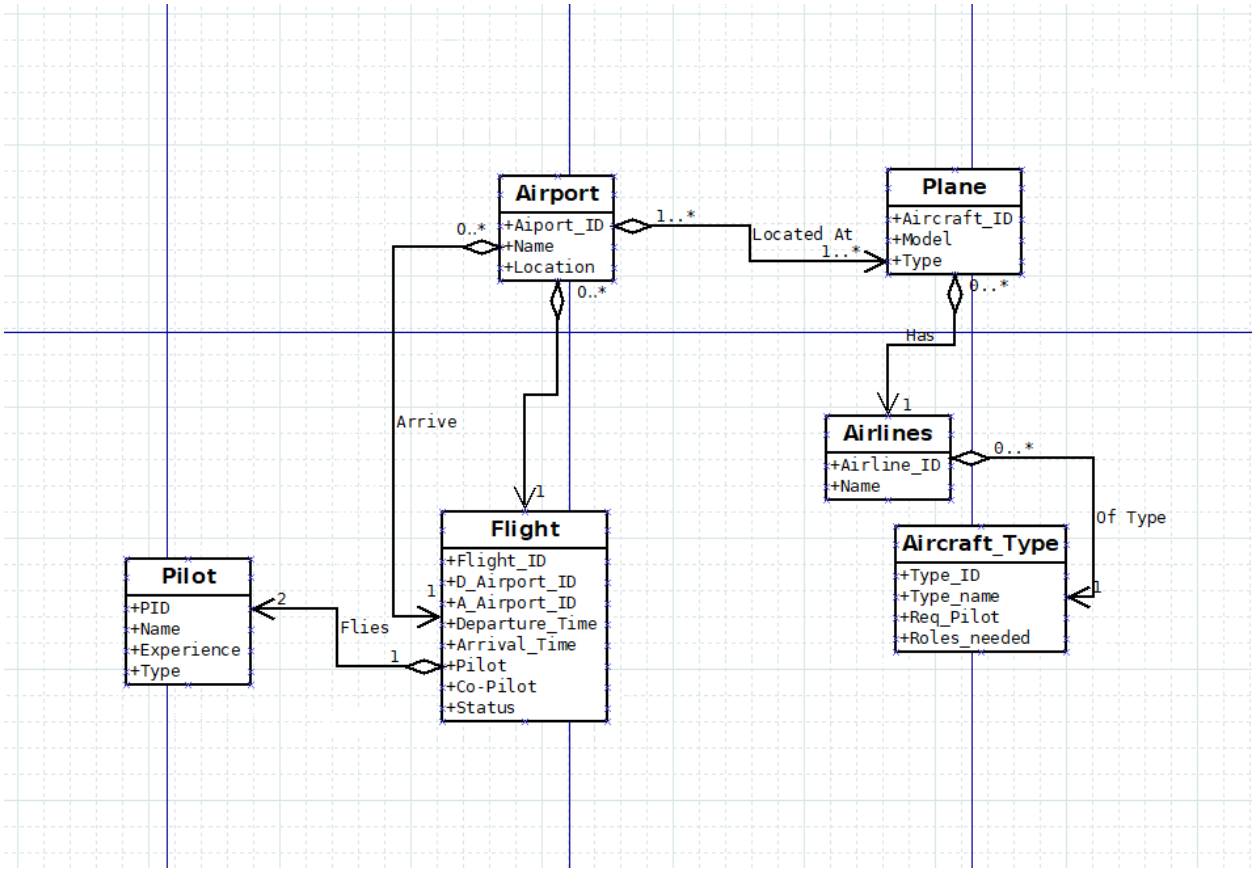

We want to model a system for management of flights and pilots. An airline operates flights. Each airline has an ID. Each flight has an ID a departure airport and an arrival airport: an airport as a unique identifier. Each flight has a pilot and a co-pilot, and it uses an aircraft of a certain type; a flight has also a departure time and an arrival time. An airline owns a set of aircrafts of different types. An aircraft can be in a working state or it can be under repair. In a particular moment an aircraft can be landed or airborne. A company has a set of pilots: each pilot has an experience level: 1 is minimum, 3 is maximum. A type of aeroplane may need a particular number of pilots, with a different role (e.g.: captain, co-pilot, navigator): there must be at least one captain and one co-pilot, and a captain must have a level 3.

Airport
+Aiport_ID
+Name
+Location
Plane
+Aircraft_ID
+Model
+Type
Located At
1..*
1..*
0..*
0..*
0..*
Has
1
Airlines
+Airline_ID
+Name
0..*
Of Type
1
Aircraft_Type
+Type_ID
+Type_name
+Req_Pilot
+Roles_needed
Arrive
1
Flight
+Flight_ID
+D_Airport_ID
+A_Airport_ID
+Departure_Time
+Arrival_Time
+Pilot
+Co-Pilot
+Status
Pilot
+PID
+Name
+Experience
+Type
2
Flies
1
1