Electronic Keyboard Method

Book 1

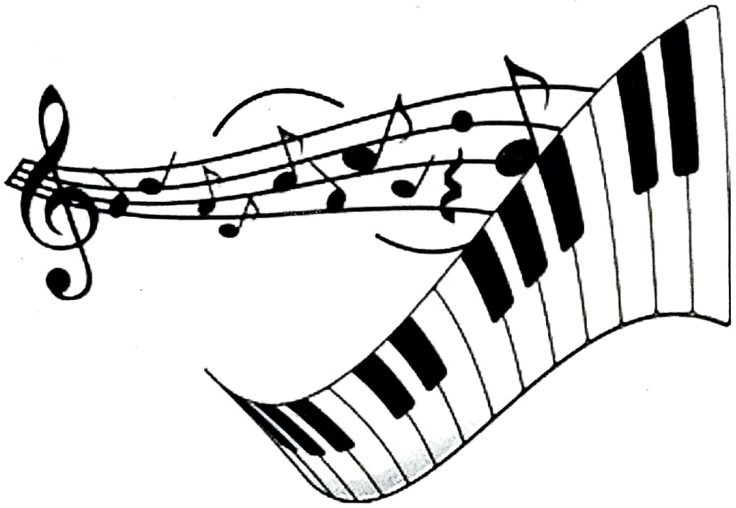

Rudiments of Music

Semibreve	𝅝	4 beats
Minim	𝅗𝅥	2 beats
Crotchet	♩	1 beat

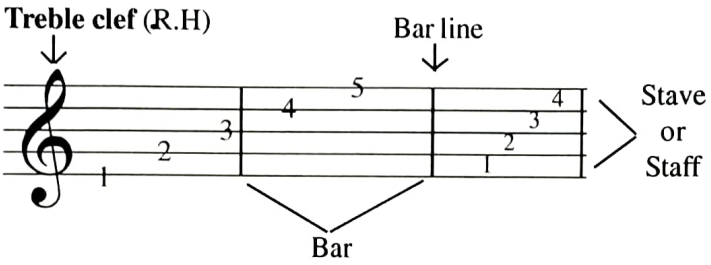

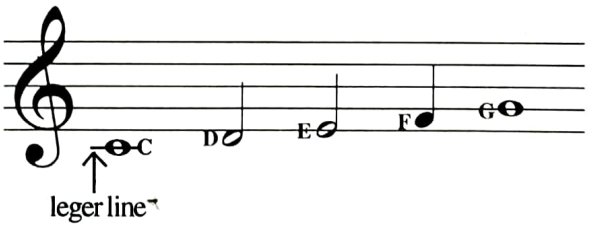

KEYBOARD

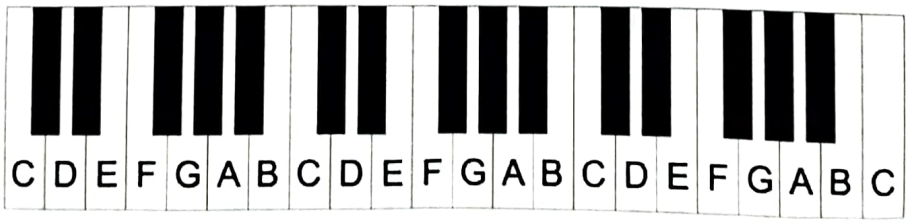

Lesson 1

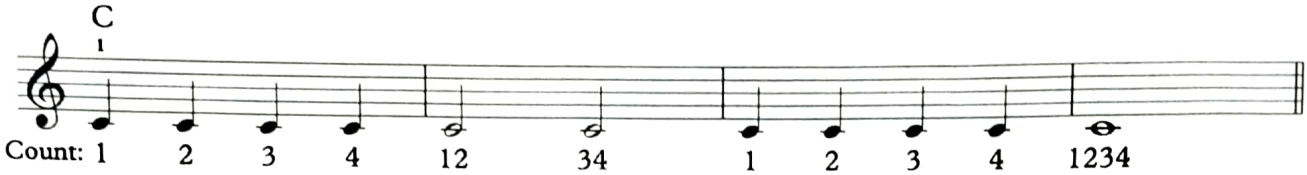
C
1
Count: 1 2 3 4 12 34 1 2 3 4 1234

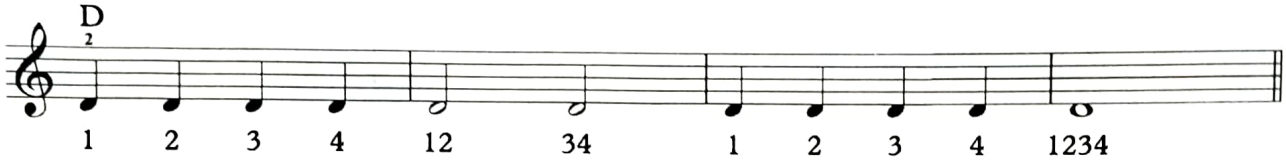
D
2
1 2 3 4 12 34 1 2 3 4 1234

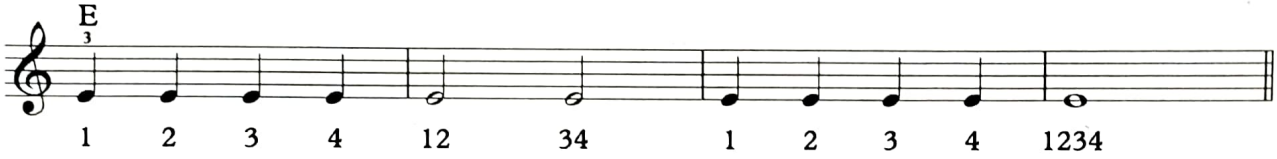
E
3
1 2 3 4 12 34 1 2 3 4 1234

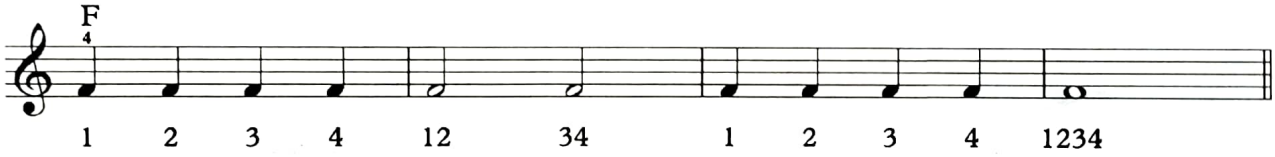
F
4
1 2 3 4 12 34 1 2 3 4 1234

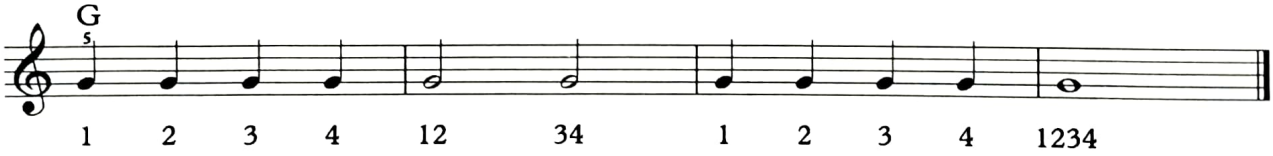
G
5
1 2 3 4 12 34 1 2 3 4 1234

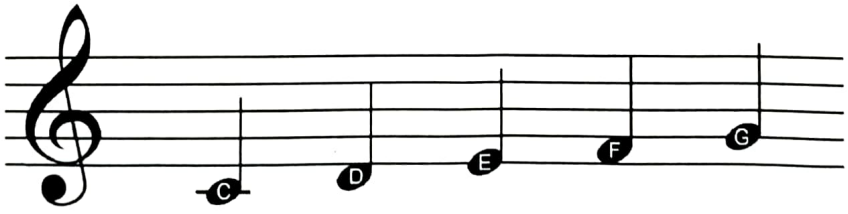
C
D
E
F
G

Lesson 2

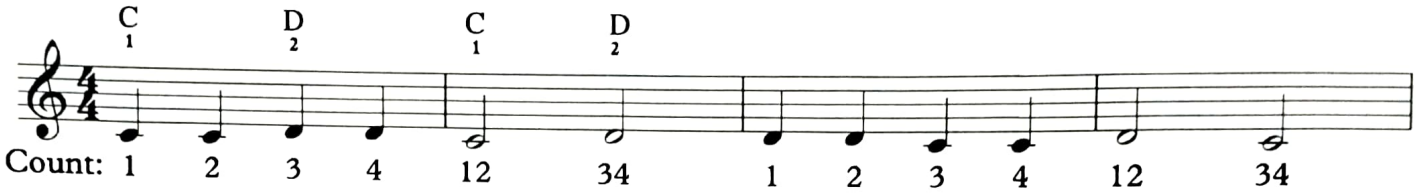

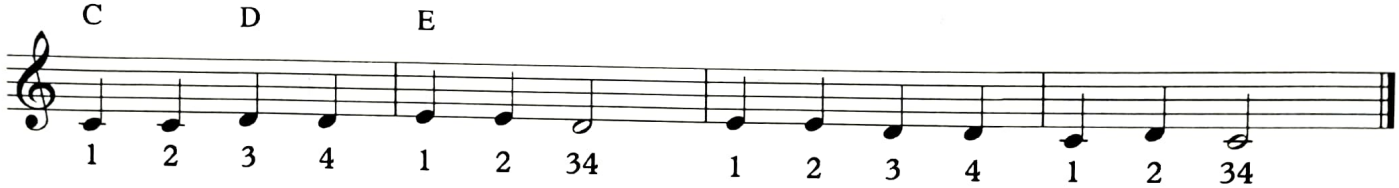

Lesson 3

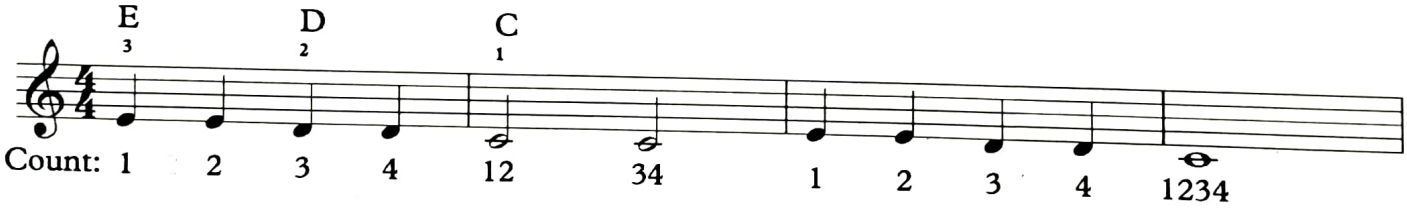

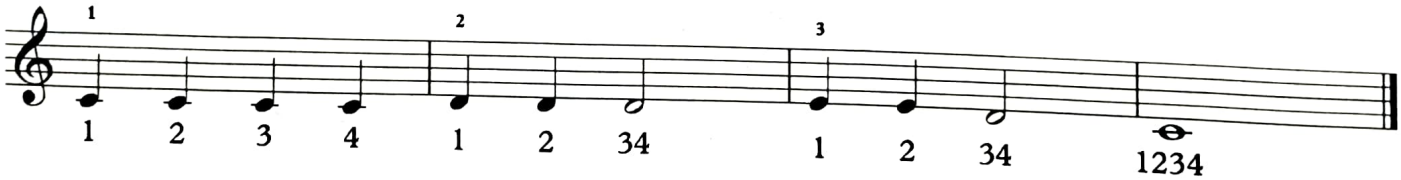

Lesson 4

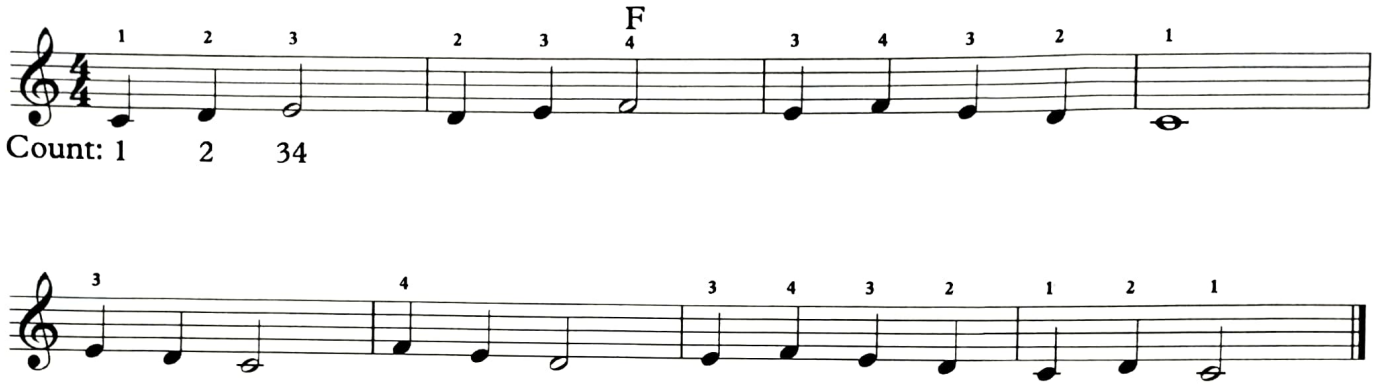

Lesson 5

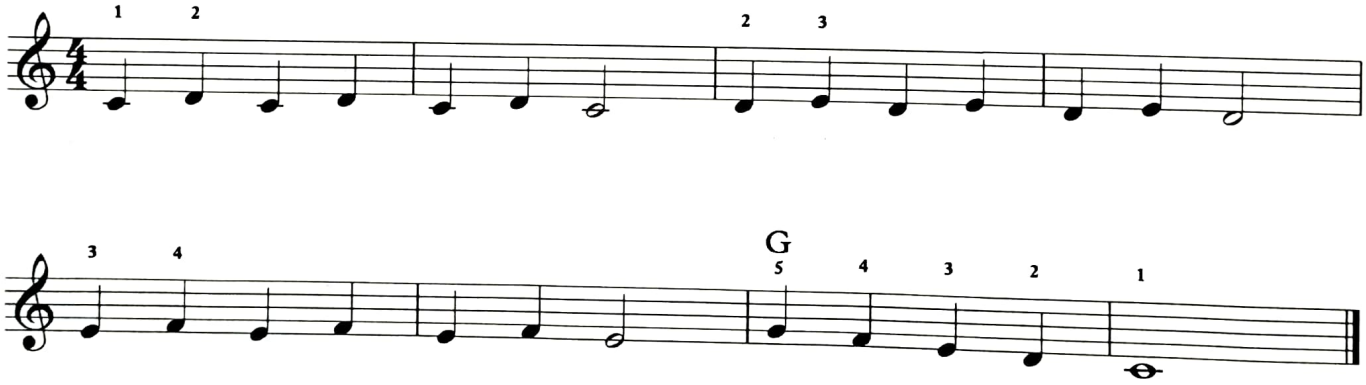

Lesson 6

Little Johny Johns

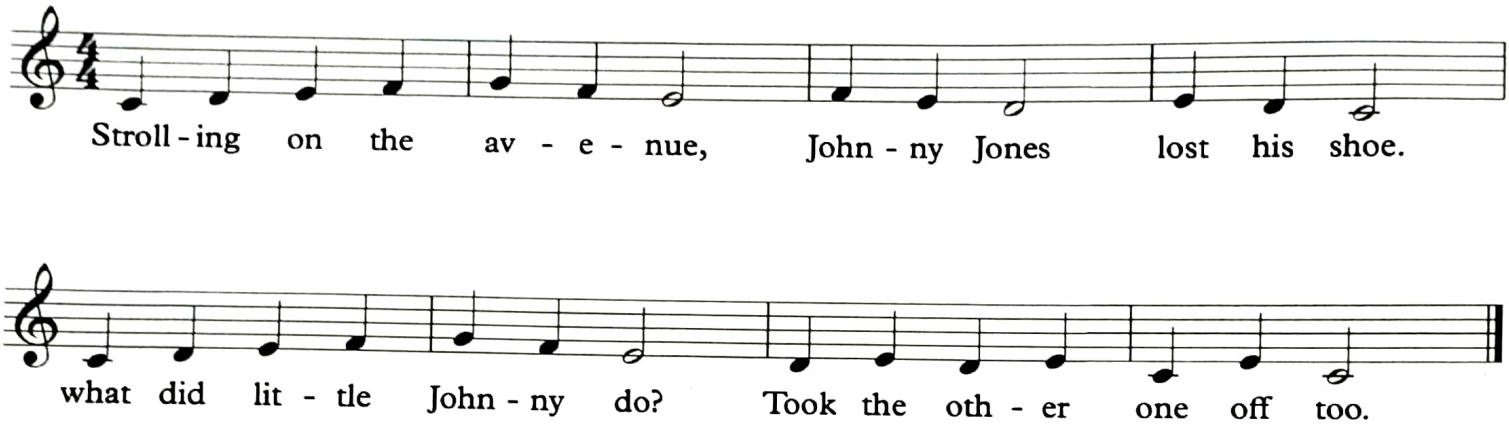

Lesson 7

Merilly, We Roll Along

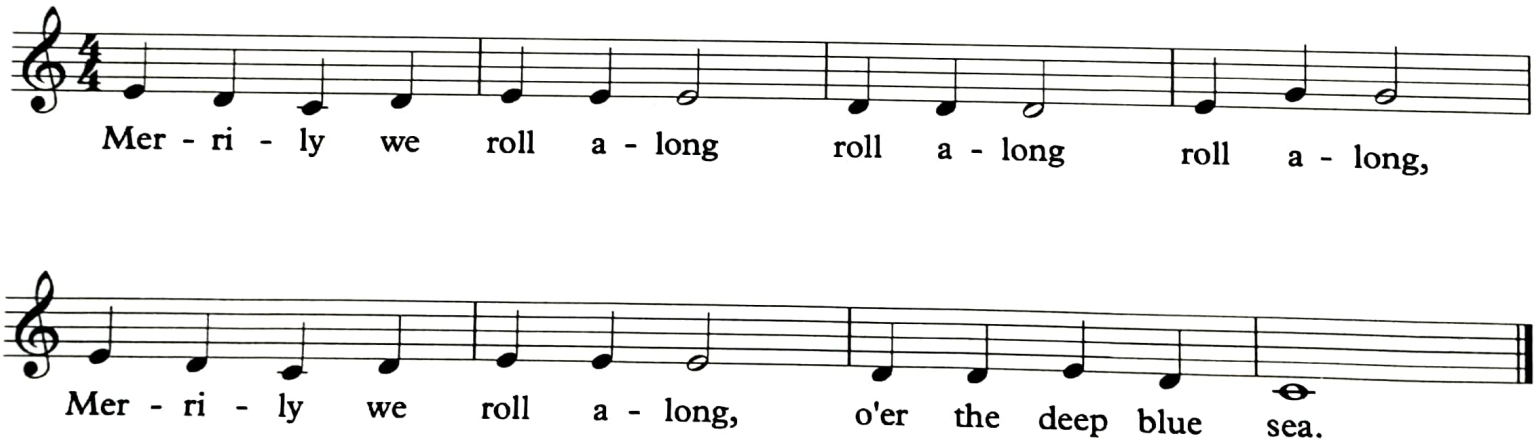

Music Theory Quiz :1

1.

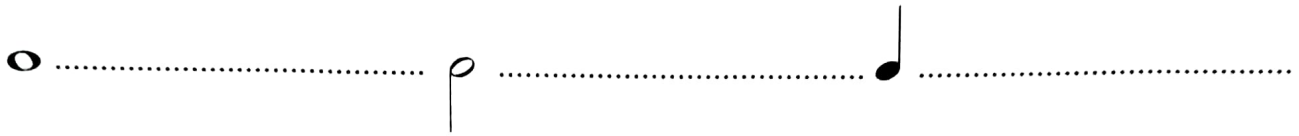

Write the names of the following notes.

2.

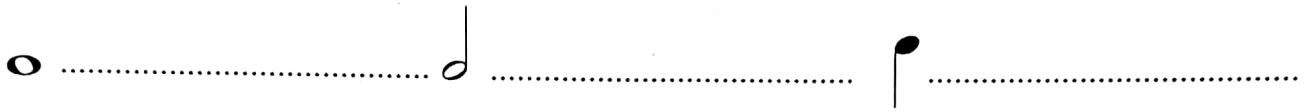

How many beats (counts) do the following get ?

3.

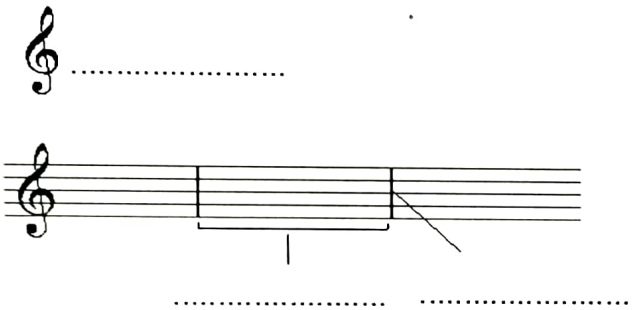

Write the name of the signs given below.

4.

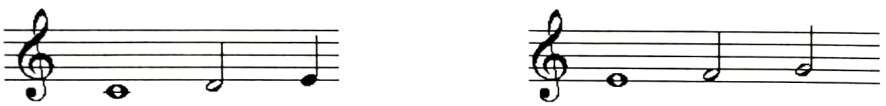

Write the letter names of the following notes.

5. A stave has ..... lines

6.

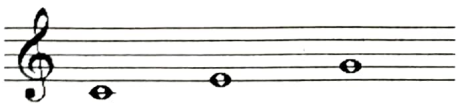

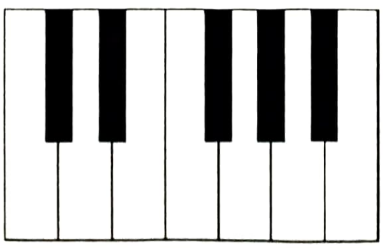

Identify the following notes on the keyboard.

Lesson 8

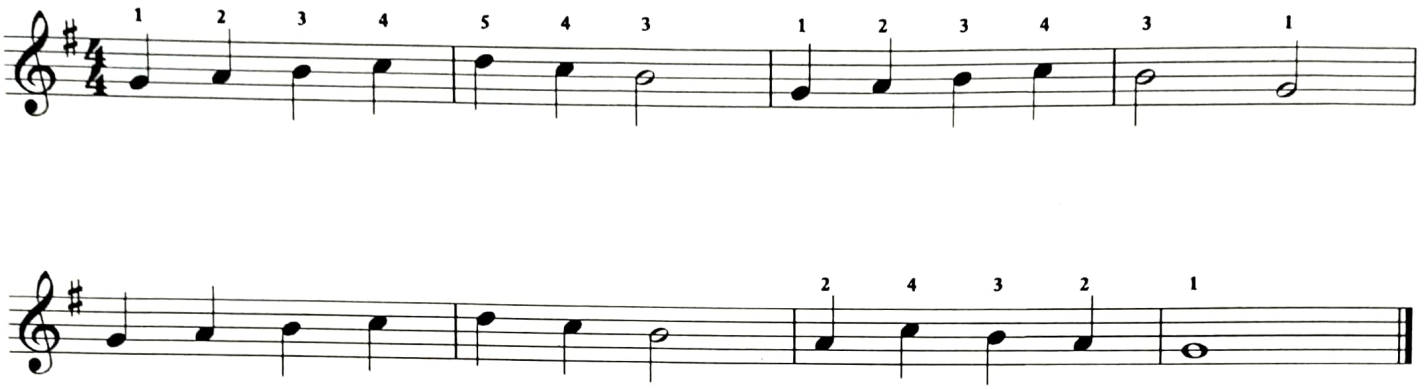

Lesson 9

Now The Day Is Over

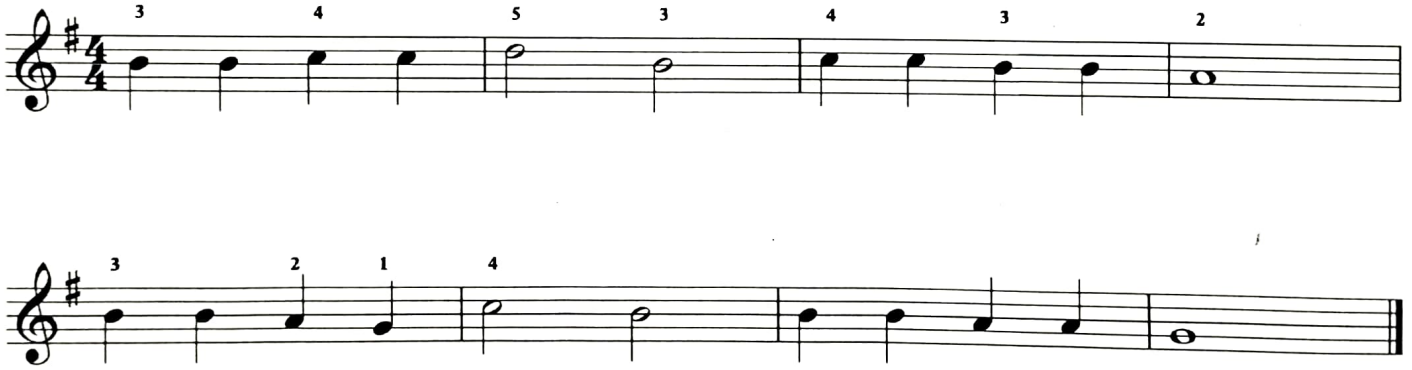

G Position

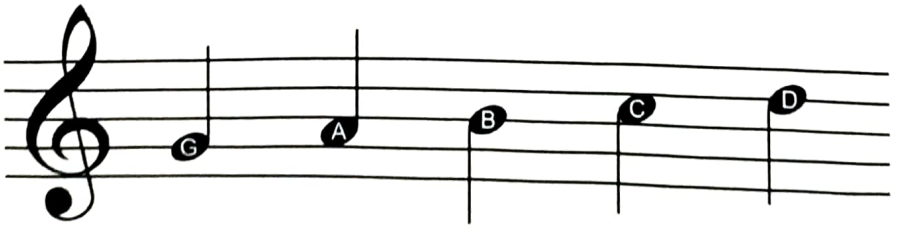

Lesson 10

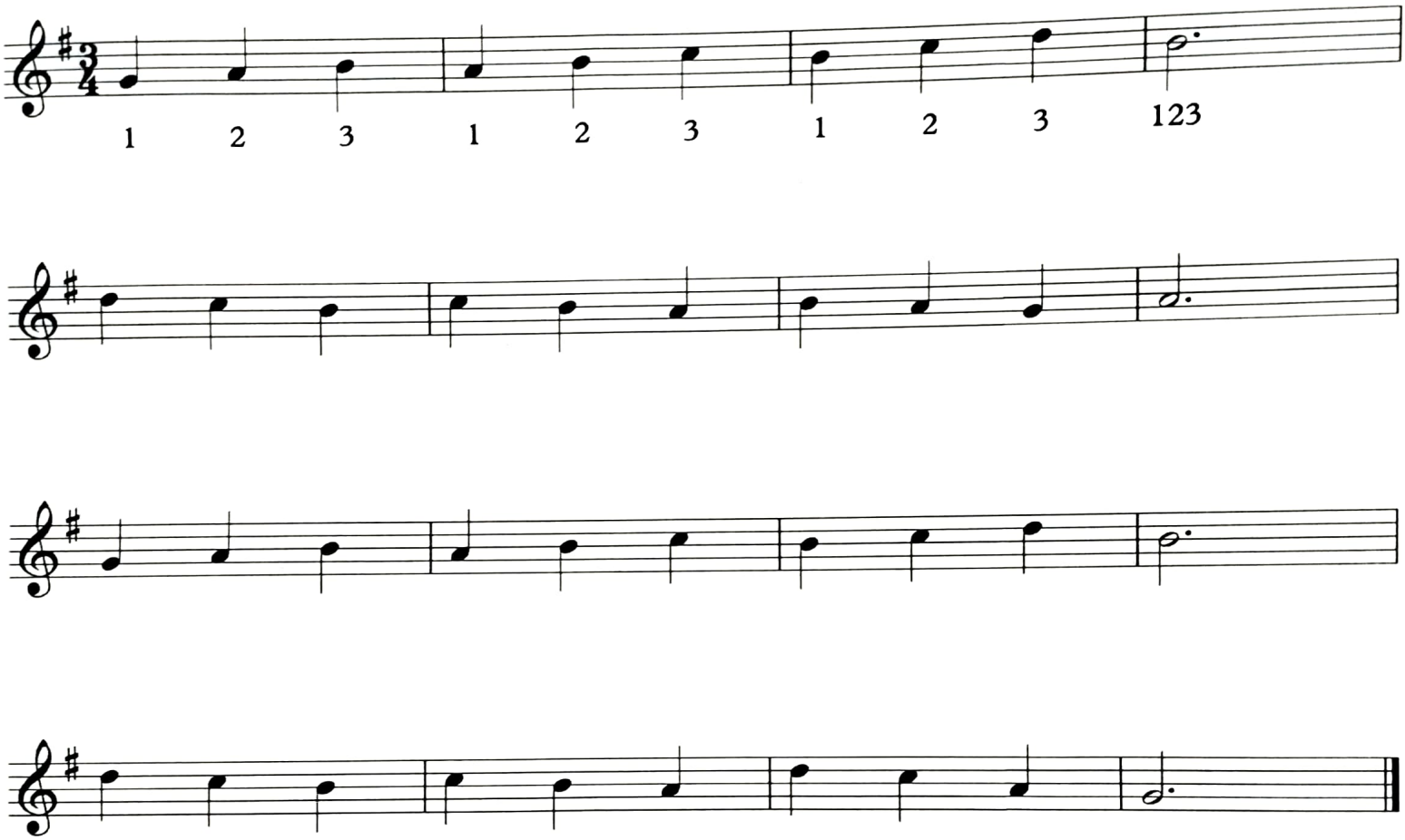

Dotted Notes

𝅗𝅥. = 4 + 2 = 6 beats

𝅗𝅥. = 2 + 1 = 3 beats

♩. = 1 + ½ = 1½ beats

Lesson 11

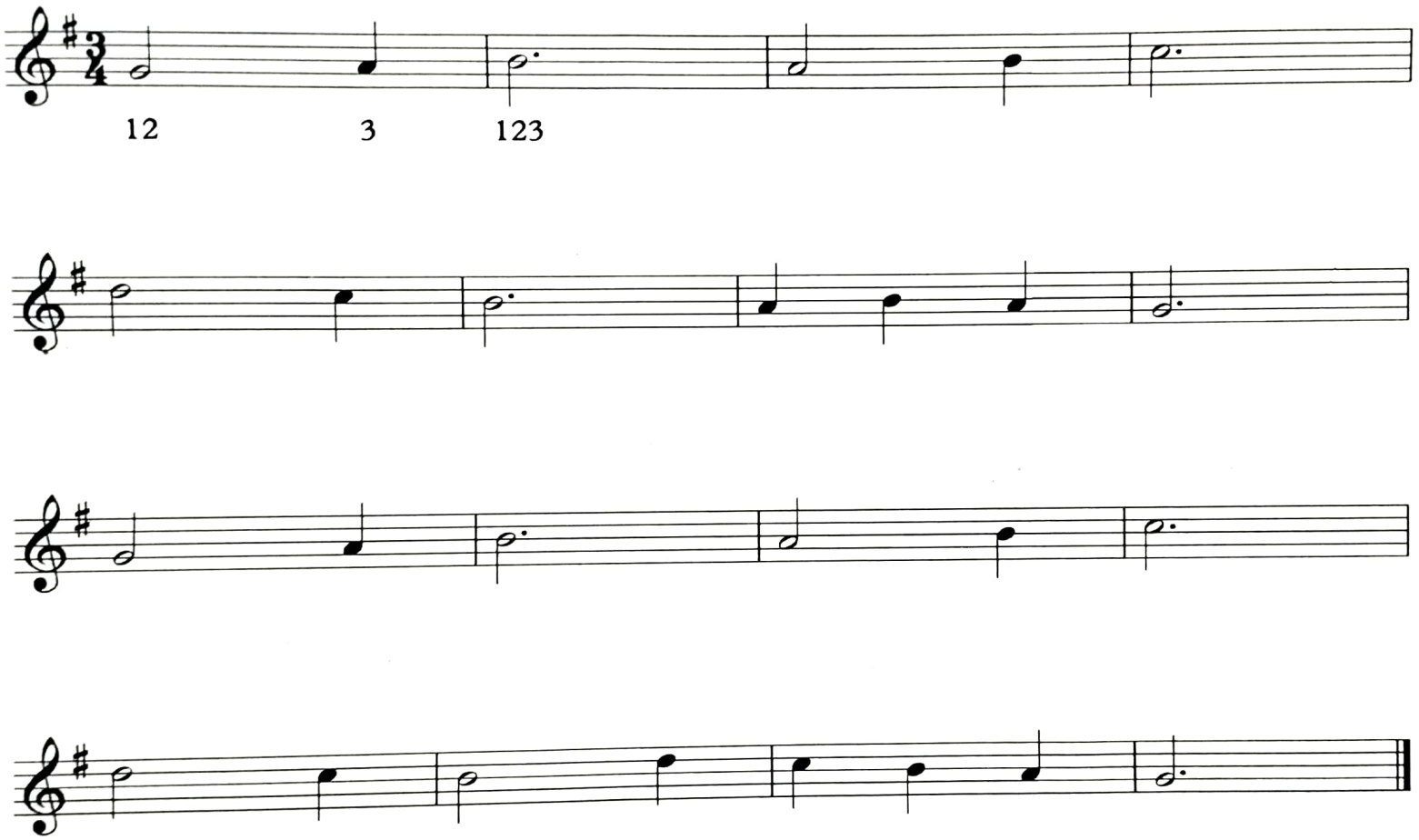

Lesson 12

Jingle Bells

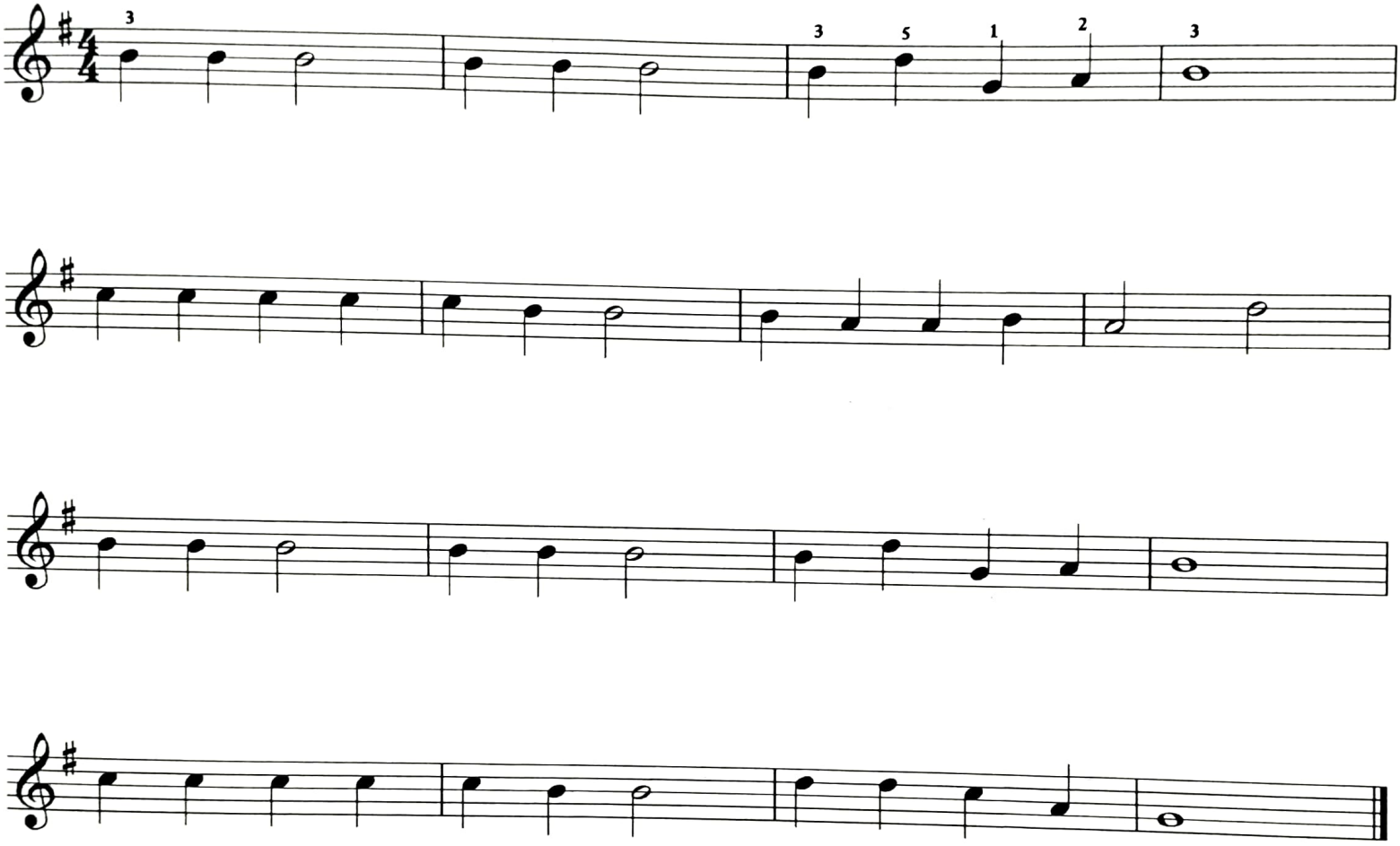

Music Theory Quiz : 2

1.

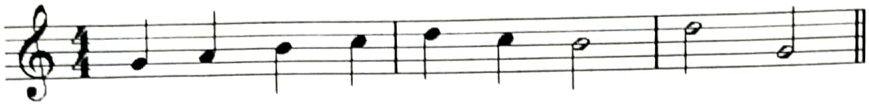

Write the letter names of the following notes.

_ _ _ _ _ _ _ _ _

2.

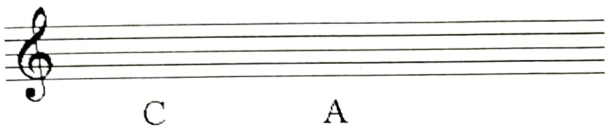

Draw the correct space note over each letter name.

C A

3.

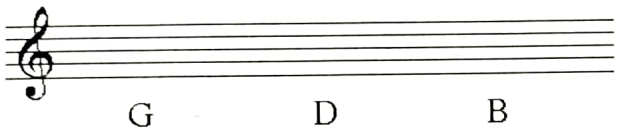

Draw the correct line note over each letter name.

G D B

4. How many counts do the following get?

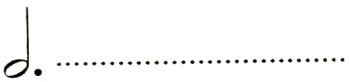 .....

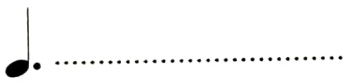 .....

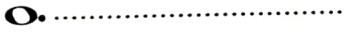 .....

5. How many beats are given to 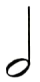 .....

6.

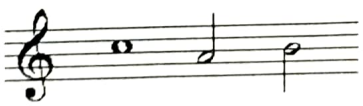

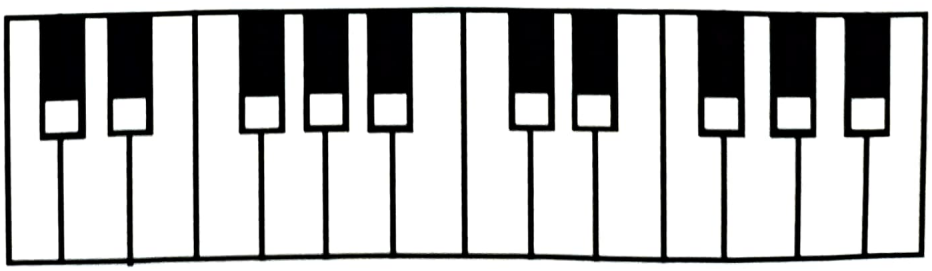

Identify the following notes on the keyboard.

Lesson 13

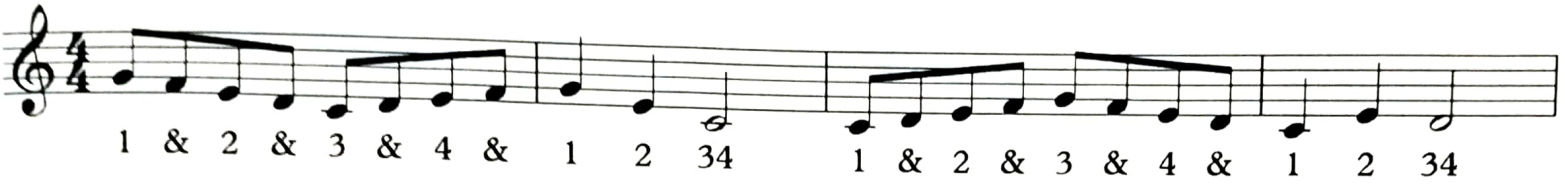

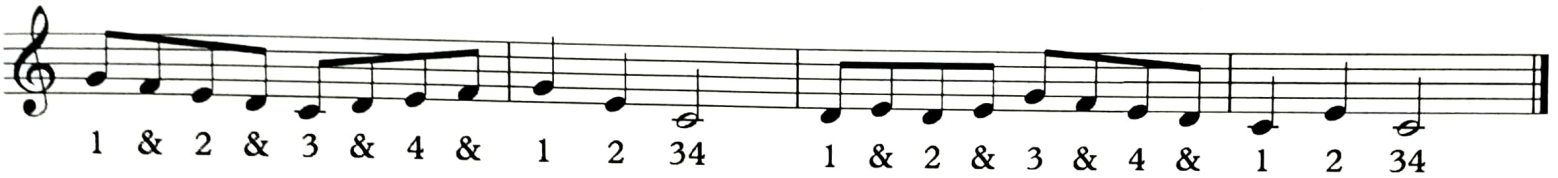

Quaver - 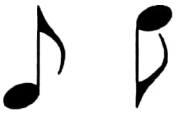 = ½ beat

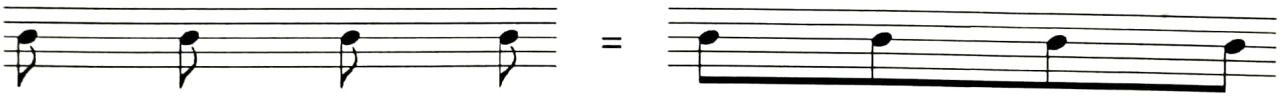

Lesson 14

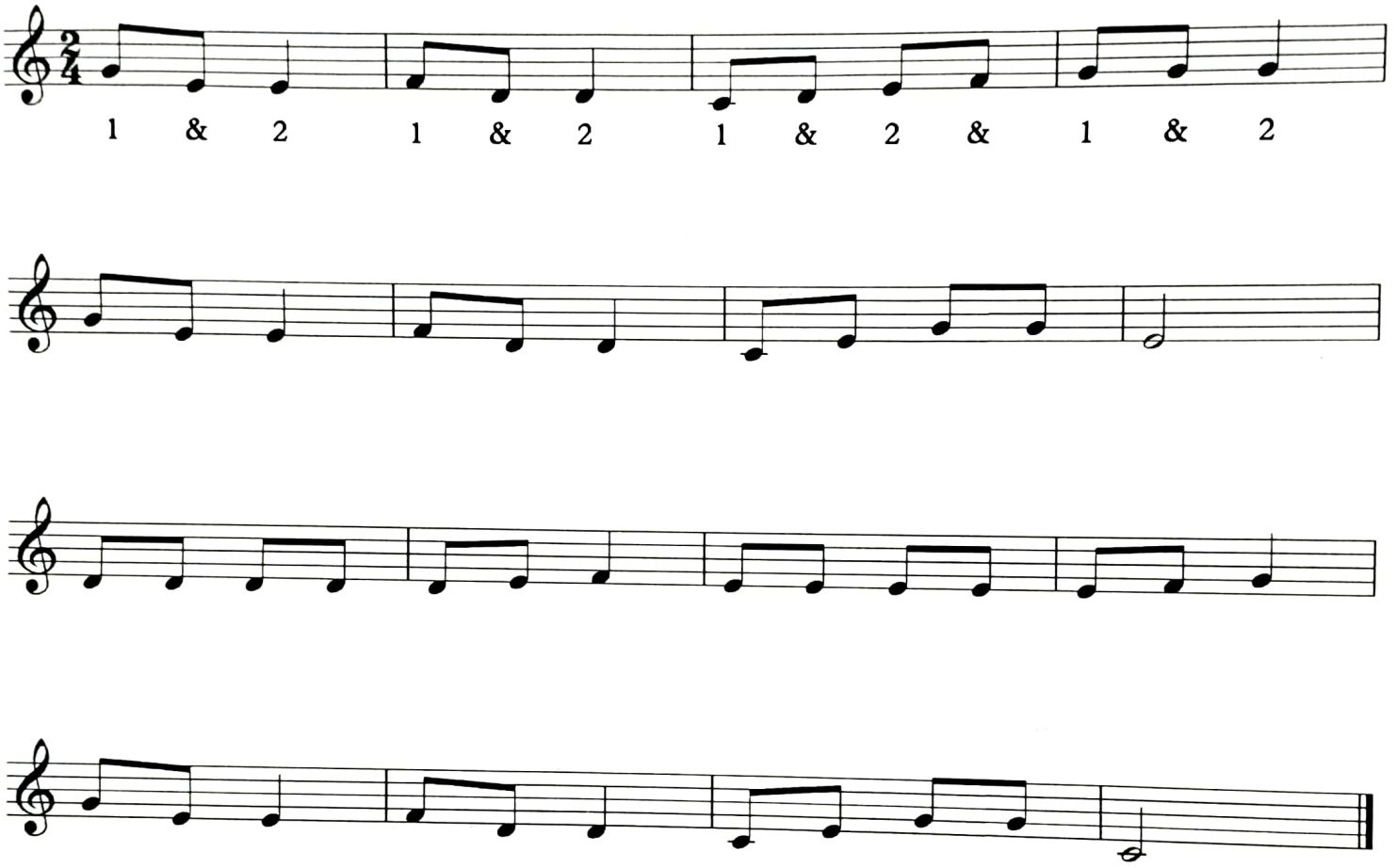

Lesson 15

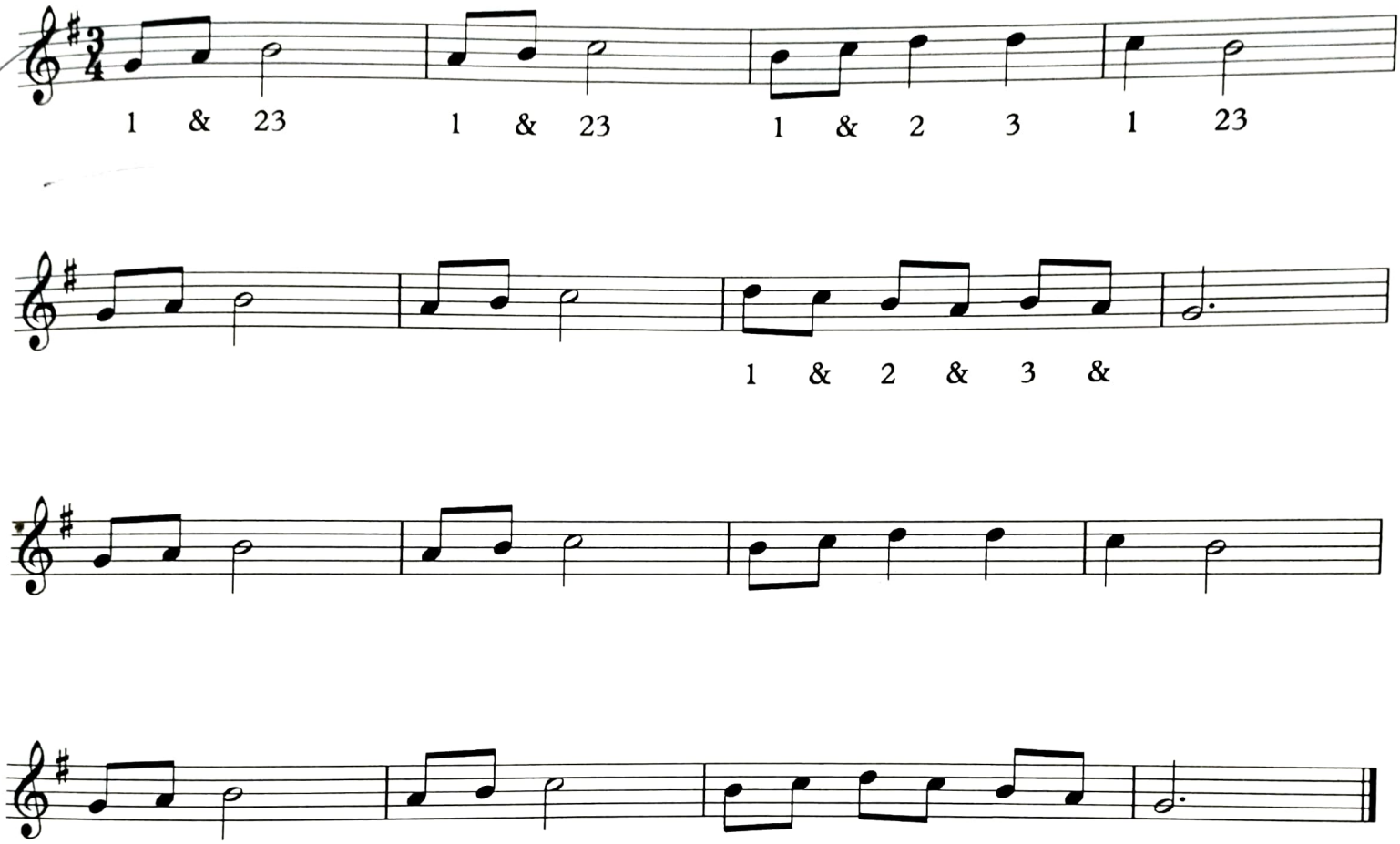

Lesson 16

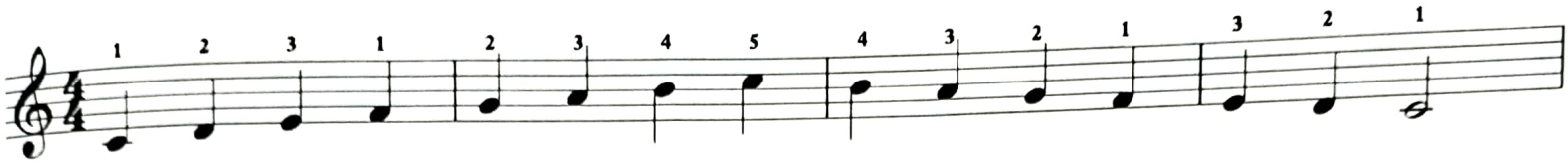
1 2 3 1 2 3 4 5 4 3 2 1 3 2 1

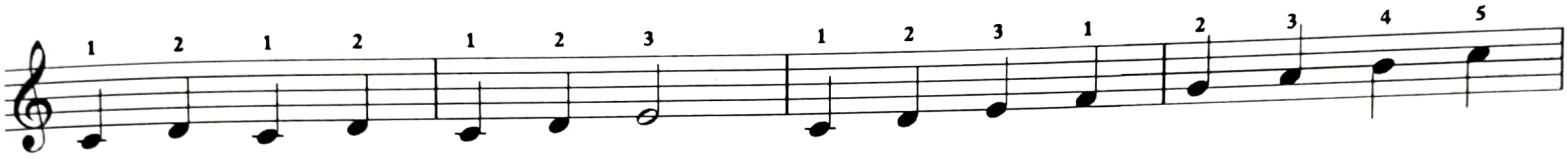
1 2 1 2 1 2 3 1 2 3 1 2 3 4 5

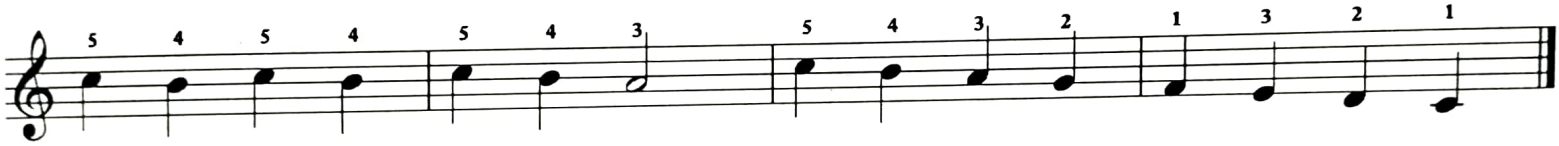
5 4 5 4 5 4 3 5 4 3 2 1 3 2 1

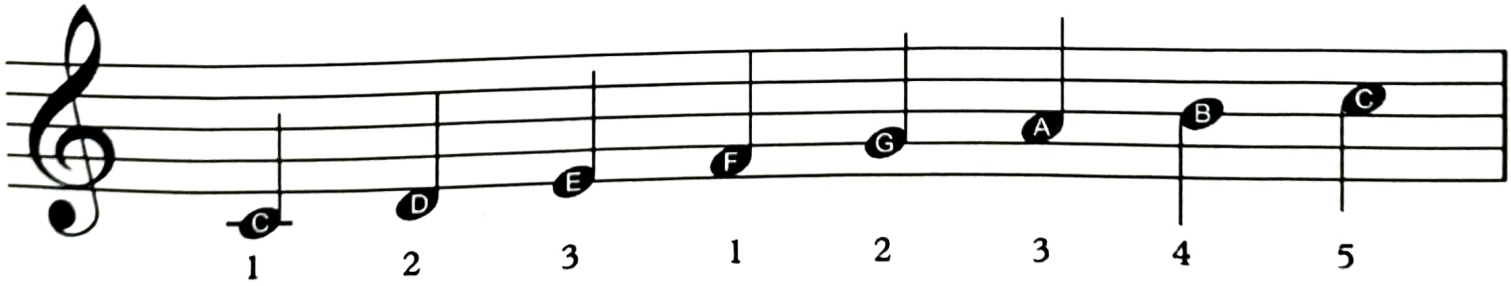
C D E F G A B C
1 2 3 1 2 3 4 5

Music Theory Quiz : 3

1. 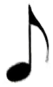 is called a .....

2 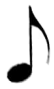 gets ..... beat.

3. Draw a quaver note .....

4.

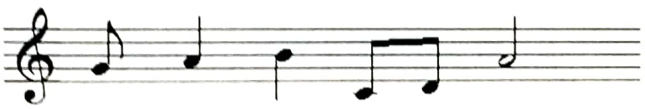

Write the letter names of the following notes.

— — — — — —

5. Two quavers can be written as 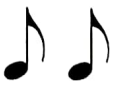 or .....

6.

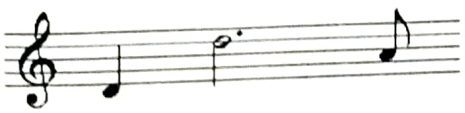

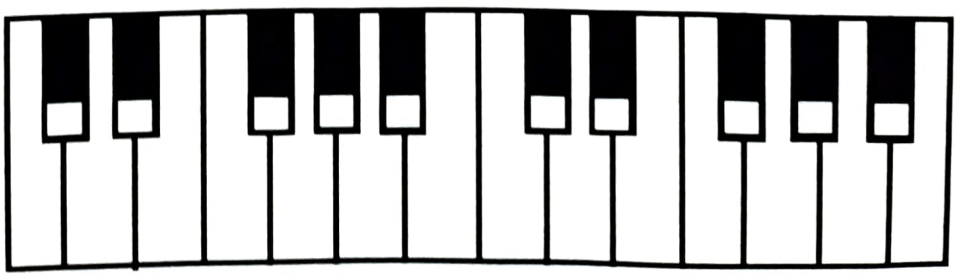

Identify the following notes on the keyboard.

Lesson 17

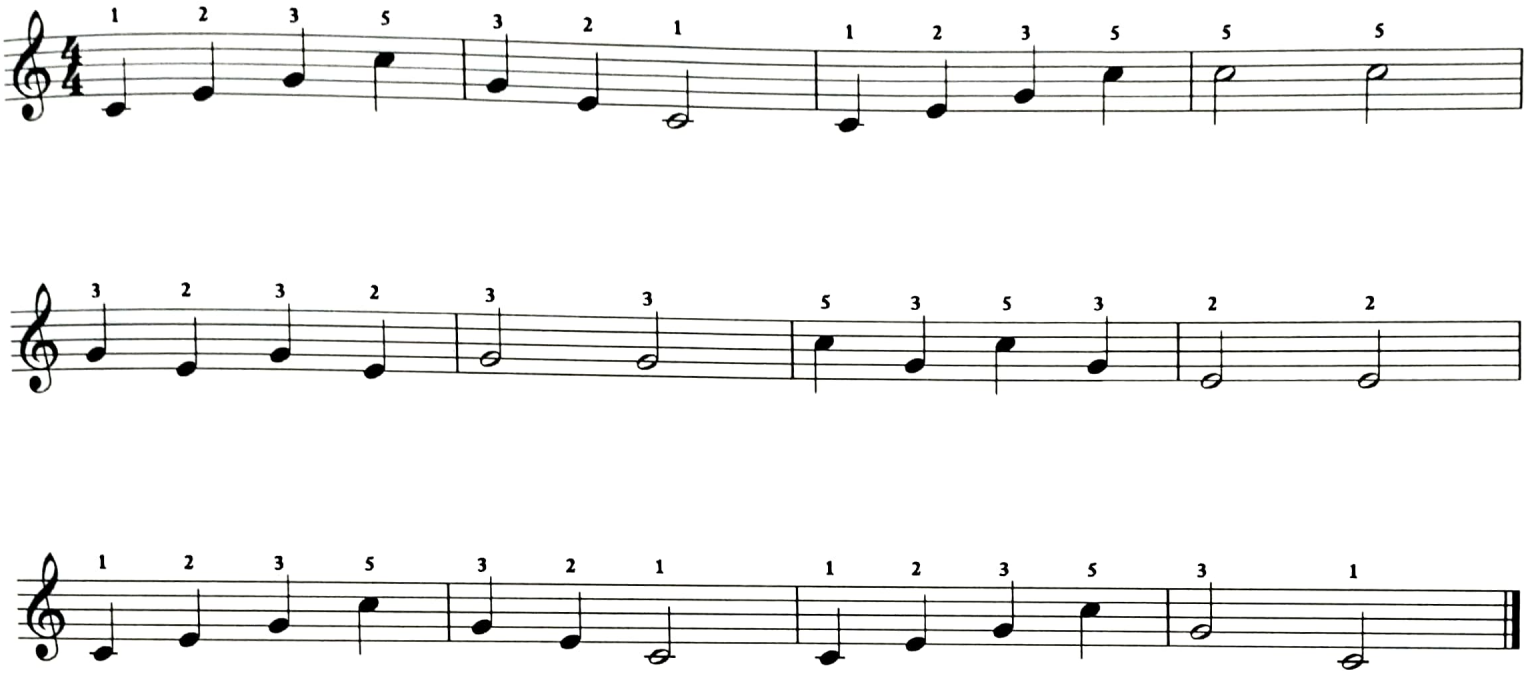

Lesson 18

Twinkle Twinkle Little Star

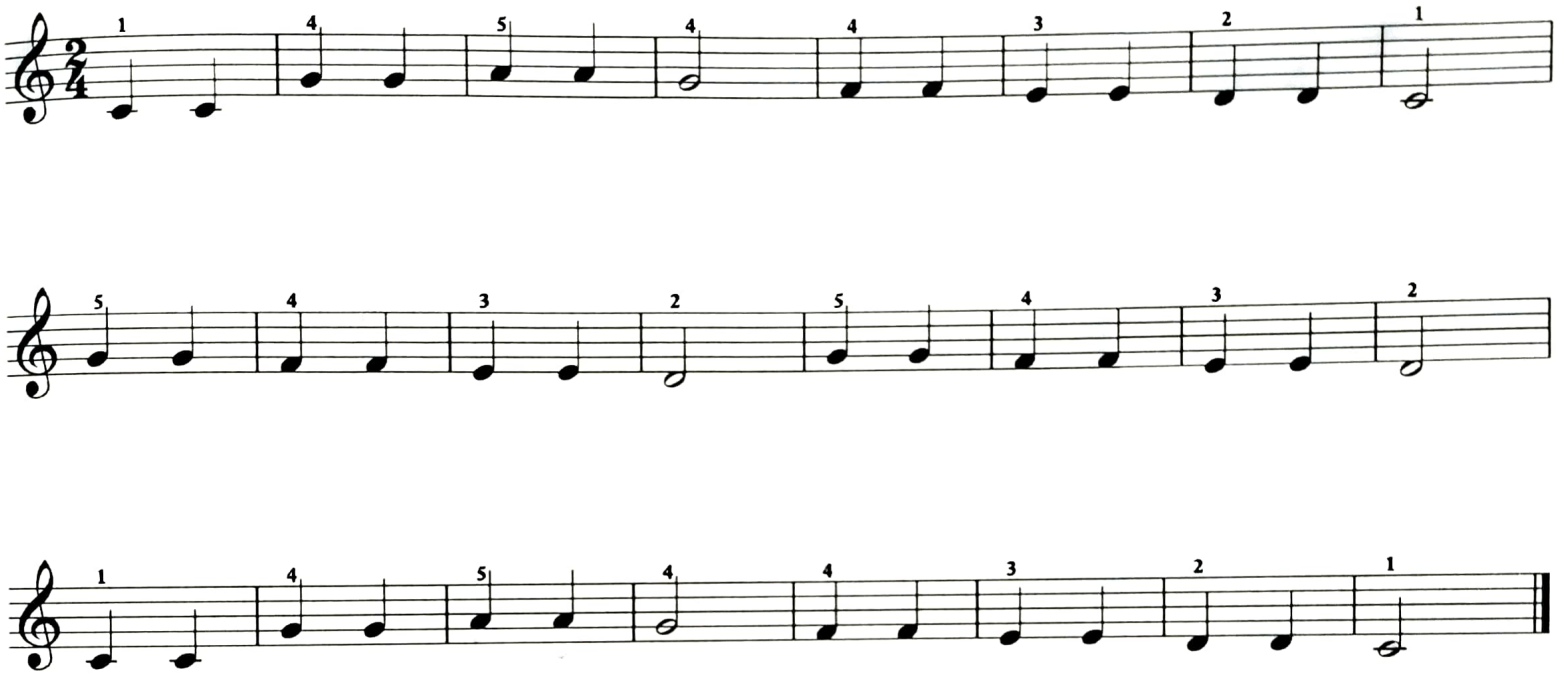

Lesson 19

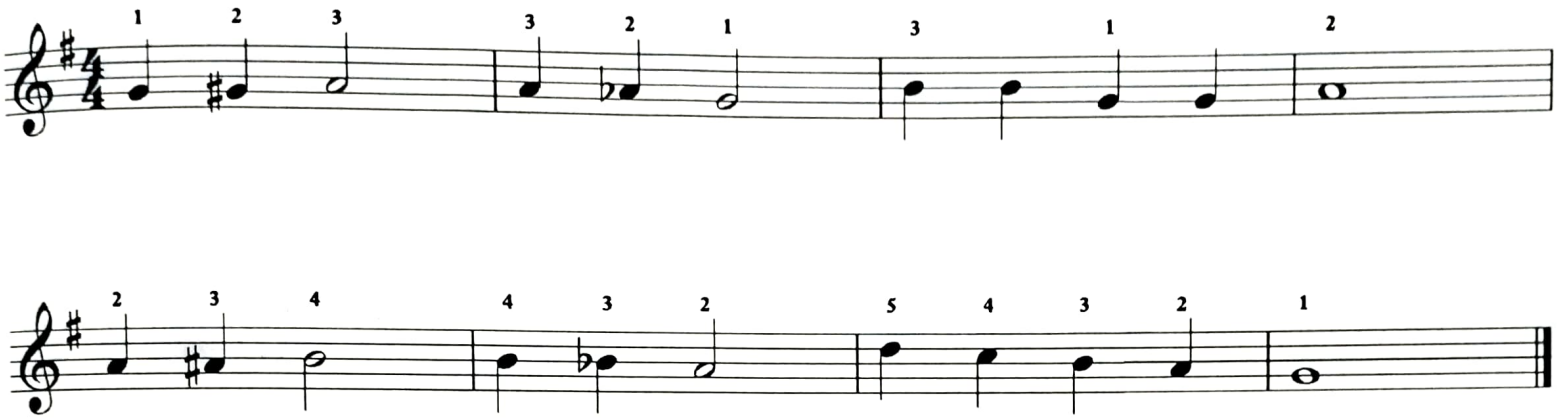

♯ SHARP SIGN before a note means play the next key to the RIGHT, whether black or white.

♭ FLAT SIGN before a note means play the next key to the LEFT, whether black or white.

Lesson 20

Old Mac Donald Had a Farm

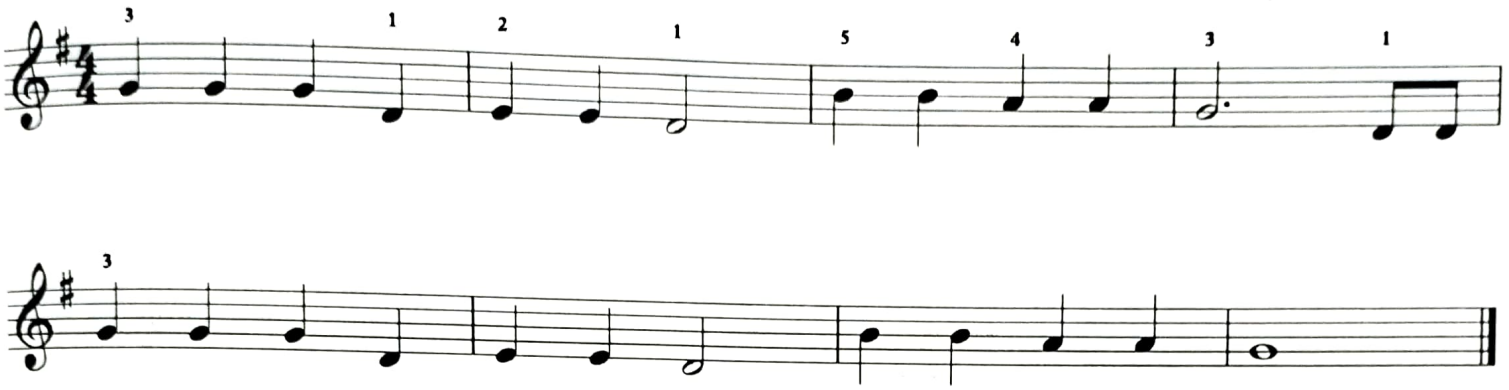

Lesson 21

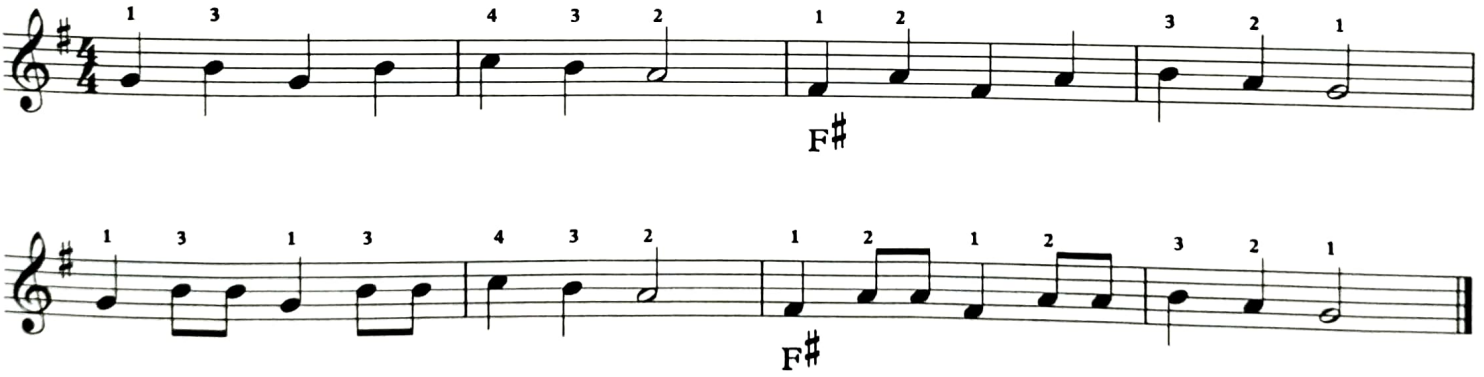

Lesson 22

Are You Sleeping

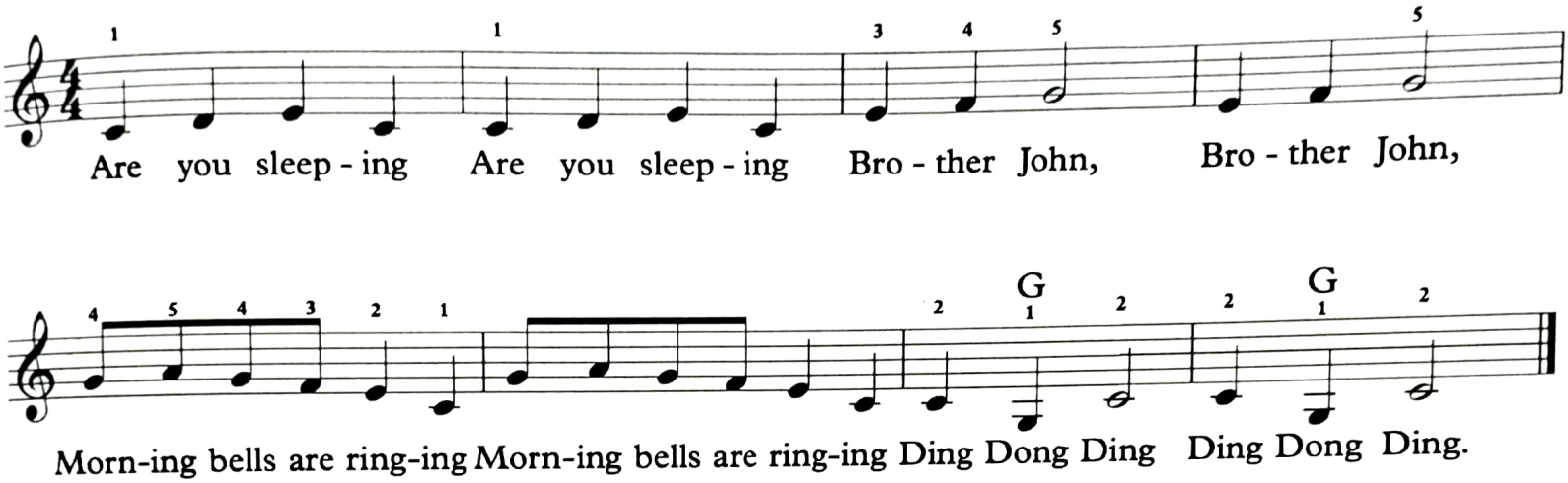

Lesson 23

Yankee Doodle

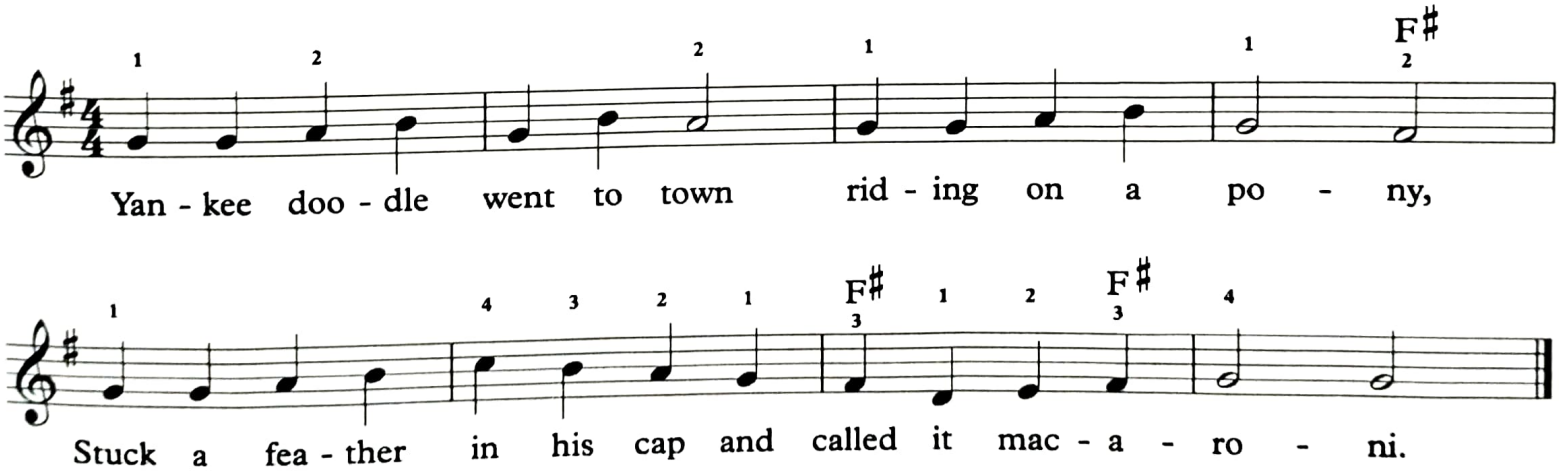

Music Theory Quiz : 4

1.

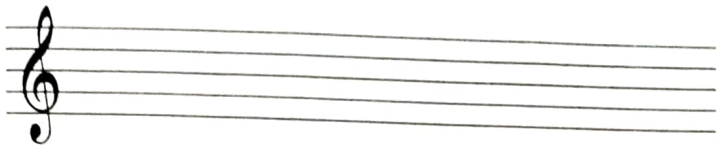

Draw the notes G, A, B and E using minim.

2. ♯ is a sign for .....

3. Sharp raises .....step

4.

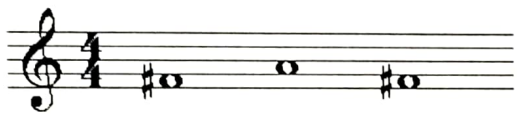

Write the letter names of the following notes.

___ ___ ___

5.

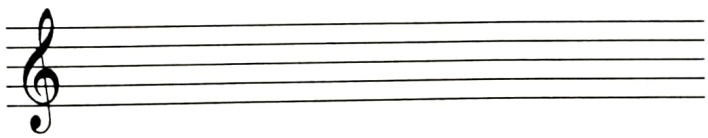

Draw minim notes for F ♯ , A and B on the Treble staff.

6.

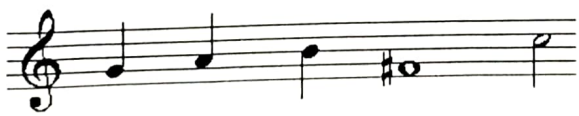

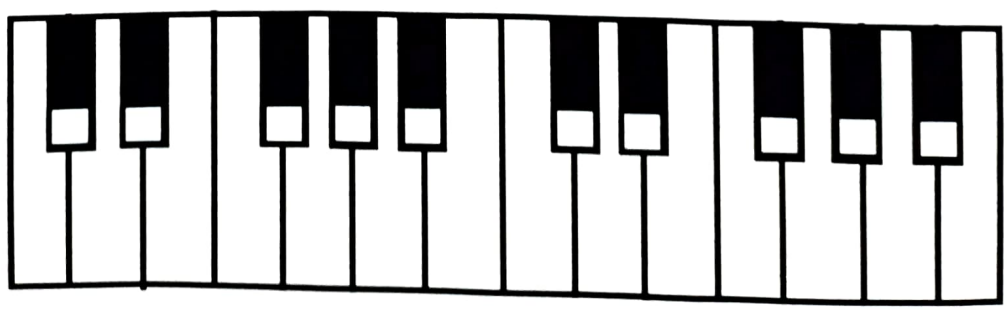

Identify the following notes on the keyboard.

Lesson 24

Left Hand Study

Exercise: 1

C	D	E	F	G	C	D	E	F	G
5	4	3	2	1	5	4	3	2	1

G	F	E	D	C	G	F	E	D	C
1	2	3	4	5	1	2	3	4	5

Exercise: 2

C	D	E	F	G	F	E	D	C
5	4	3	2	1	2	3	4	5

C	D	E	F	G	F	E	D	C
5	4	3	2	1	2	3	4	5

Exercise: 3

C	E	D	F	E	G	F	D	C
5	3	4	2	3	1	2	4	5

Exercise: 4 (C Major Scale)

C	D	E	F	G	A	B	C^1
5	4	3	2	1	3	2	1

C^1	B	A	G	F	E	D	C
1	2	3	1	2	3	4	5

Exercise: 5 (C Major Arpeggio)

C	E	G	C^1	G	E	C
5	4	2	1	2	4	5

Lesson 25

Playing Accompaniment with Left hand

Style: 8 beat
Tempo: 72

Exercise :1

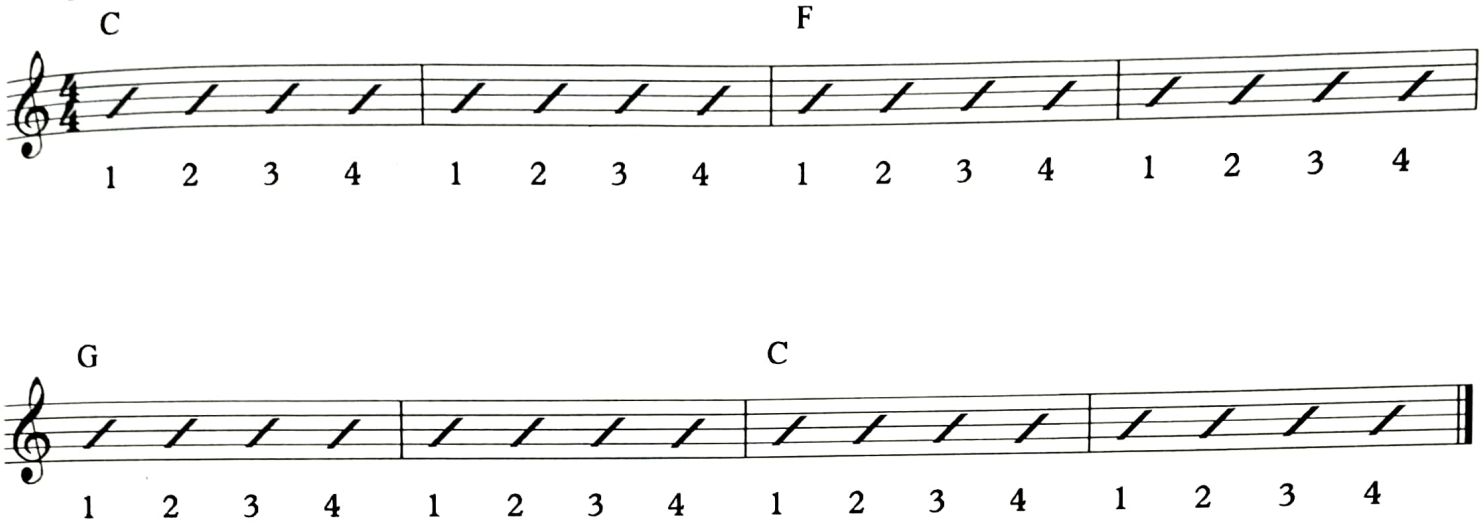

Exercise :2

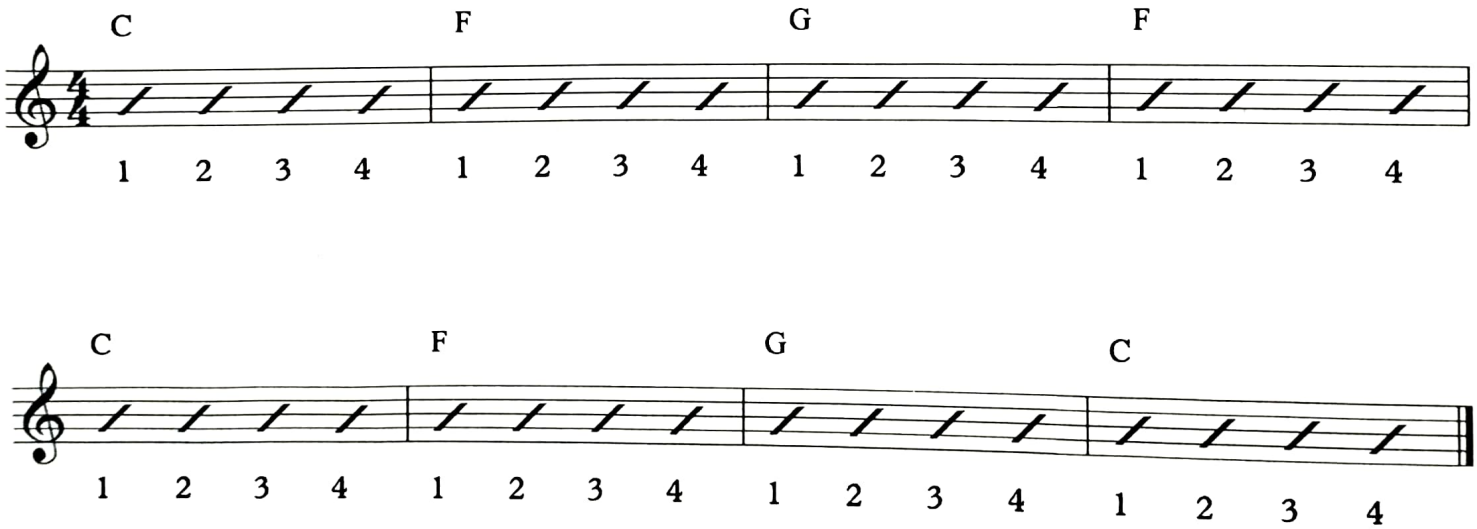

Exercise :3

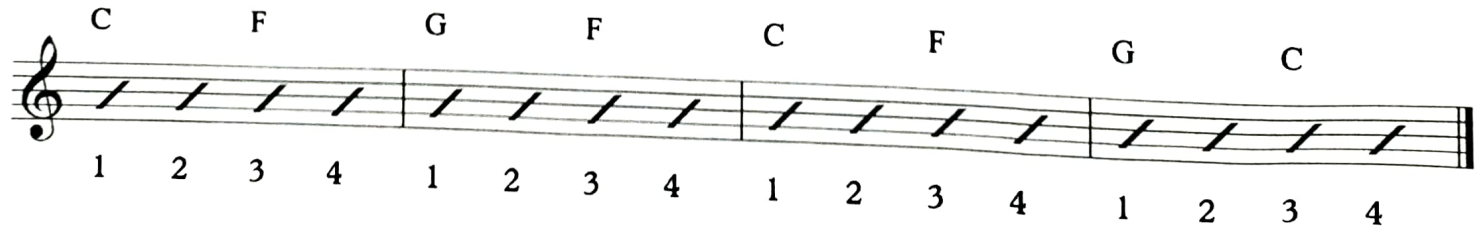

Lesson 26

Merrily, We Roll Along

Voice: Trumpet
Style: 8 beat
Tempo: 72

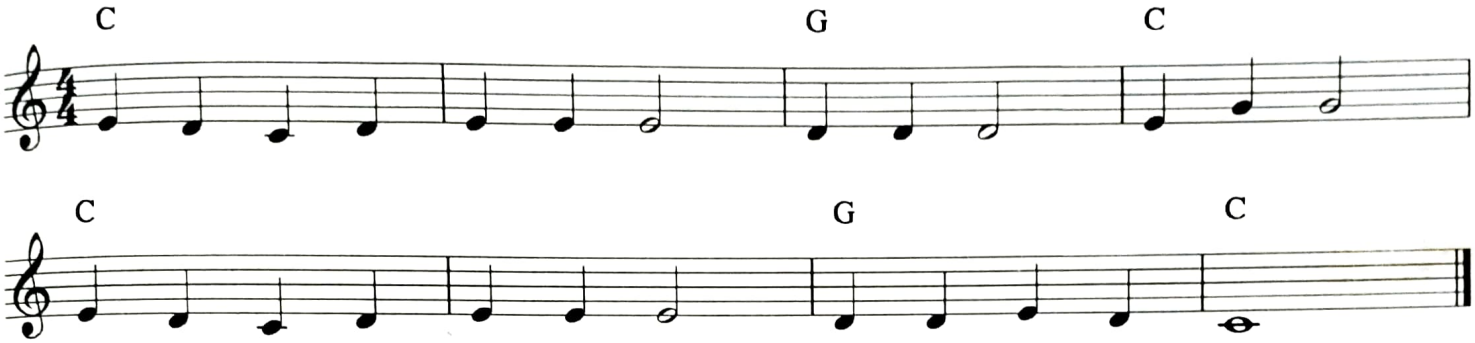

Lesson 27

Voice: Piano
Style: 8 beat
Tempo: 72

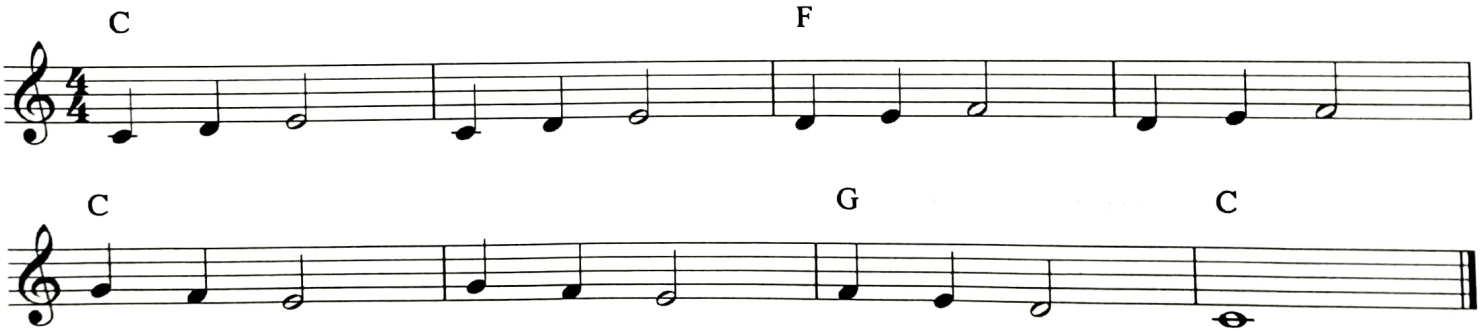

Lesson 28

Voice: Strings
Style: 8 beat
Tempo: 72

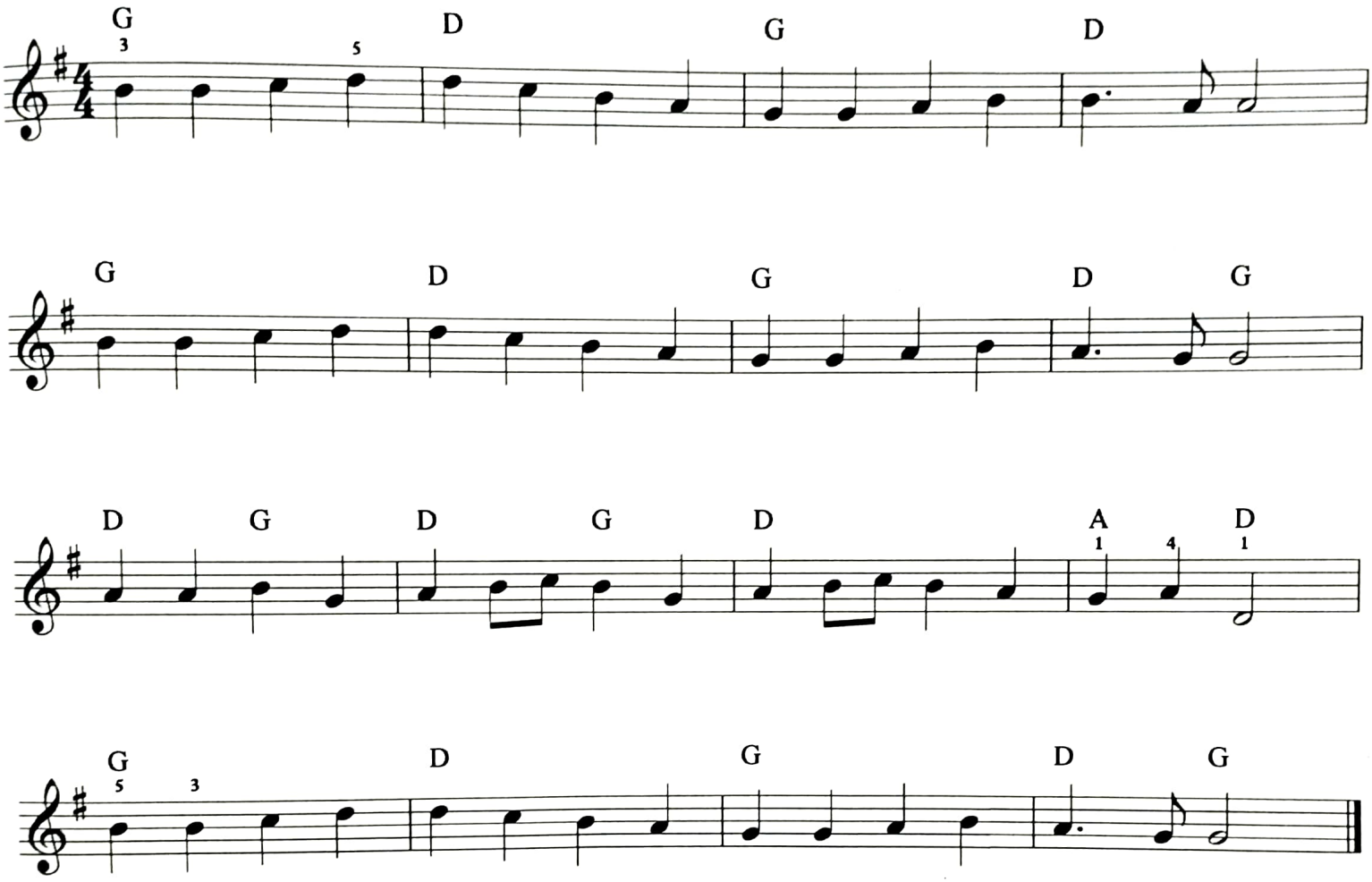