## Generated Questions

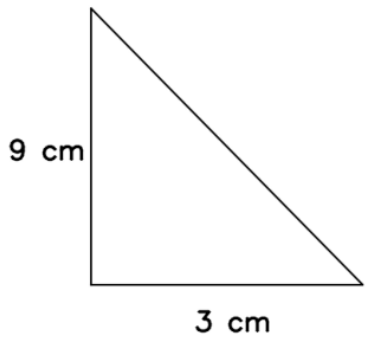

The lengths of the two legs of a right-angled triangle are 3 cm and 9 cm. Find the length of the hypotenuse.

a) 10 cm

b) 12 cm

c) 15 cm

d) 18 cm

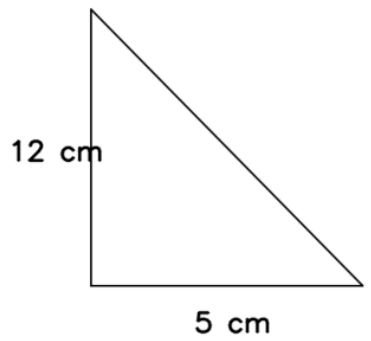

In a right-angled triangle, the lengths of the two legs are 5 cm and 12 cm. Find the length of the hypotenuse.

## Generated Questions

a) 13 cm

b) 17 cm

c) 7 cm

d) 11 cm

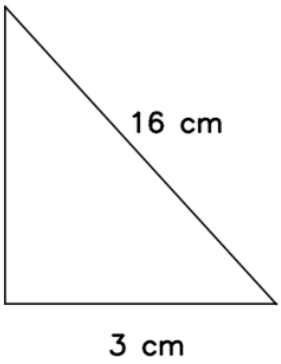

The hypotenuse of a right-angled triangle is 16 cm and one leg is 3 cm. Find the length of the other leg.

a) 13 cm

b) 15 cm

c) 11 cm

d) 9 cm