First Class Driving School

Paper 13

Contact:0777 388 989 /0715 093 097

1.

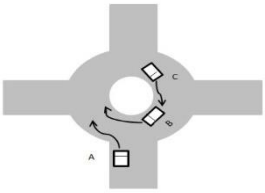

Which car goes last?

a) C b)A c) B

2.

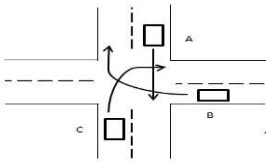

Which car goes last?

a)C b)B c)A

3. Class 1 (one) driver's applicants must have the age of

a) 16 b) 17 and defensive c) 25 and medical

4. The correct sequence of a robot is

a) Green, Red, Amber

b) Red, Green, Amber

c) Red, Amber, Green

5.

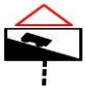

At this sign i must

a) Engage breaks continuously b) Engage lower gear c) Engage higher gears

6. When travelling at 60km/hr the reaction distance is

a) 27,7m b)8.3m c) 16.7m

7. Which vehicle cannot have a fire extinguisher?

a) Motor cycle b) Motor parked at home c) Registered motor travelling on the road

8.

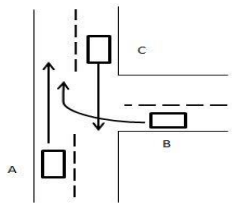

Which car has the right of way?

a) C b)B c)A

9. When entering a robot controlled intersection and already crossed pedestrian crossing line

a) Stay were you are b) Turn to the left c) Reverse your vehicle

10. Which vehicle does not have a reverse gear?

a) Combine harvester b) Motor Cycle c) Tractor

11. When you drive behind another vehicle at night

a) You put your headlights on but at bright beam

b) You dip your headlights

c) You switch off your light

12.

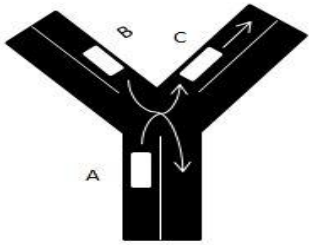

Which car moves first?

a) A b)B c)C

13. When involved in a serious accident

a) Report to the hospital within 24hrs

b) Report to the police immediately or within 24 hrs

c) Proceed with your journey if it is safe to do so

14.

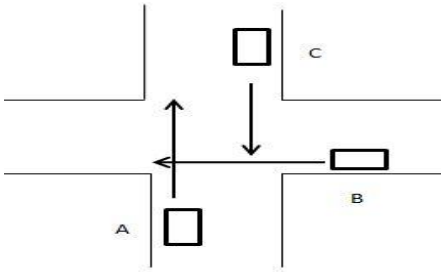

Which car gives the right of way?

a) Car B b) Car C c) Car A

15.

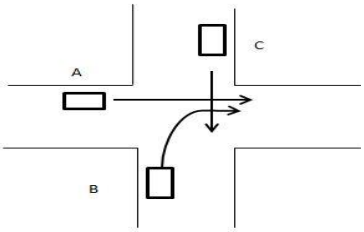

Which car is breaking the law?

a) A b)B c) C

16. How many classes of road signs do we have in Zimbabwe?

a) 50 b)5 c)55

17.

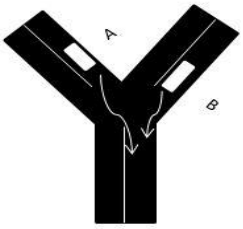

Which car gives the right of way?

a) A b)B c)C

18. If you see an L plate displayed on vehicle in front of you what do you do

a) Increase speed and overtake
b) Reduce speed and drive cautiously
c) Put on hazards

19. At what distance do you put a reflective triangle?

a) 7.5m b) 30-50m c) 15-20m

20.

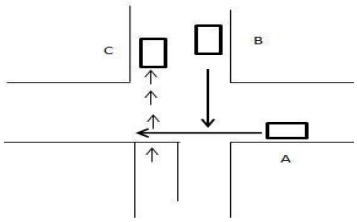

Which car is breaking the law?

a) C b)B c)A

21.

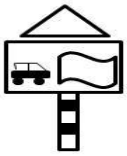

What do you do when seeing this sign?

a) Stay off the road

b) Reduce speed and exercise caution

c) Engage lower gear

22. How many reflecting triangles does a lorry carrying trailers have?

a) 2 b)3 c)6

23. When travelling at 120km/h total stopping distance is

a) 113.3m b) 130.0m c)16m

24. When travelling at 75km/h behind a vehicle you do not intend to overtake you leave a gap of

a) 3 cars b) 4 cars c) 5 cars

25. The broken white line in conjunction with arrows has

a) Informative message

b) Regulatory effect & driver must obey

c) Danger warning effect