Homework 3

>>NAME HERE<<
>>ID HERE<<

Instructions: Although this is a programming homework, you only need to hand in a pdf answer file. There is no need to submit the latex source or any code. You can choose any programming language, as long as you implement the algorithm from scratch.
Use this latex file as a template to develop your homework. Submit your homework on time as a single pdf file to **Gradescope**. Please check Piazza for updates about the homework.

1 Questions (50 pts)

1. (9 pts) Explain whether each scenario is a classification or regression problem. And, provide the number of data points (n) and the number of features (p).

   (a) (3 pts) We collect a set of data on the top 500 firms in the US. For each firm we record profit, number of employees, industry and the CEO salary. We are interested in predicting CEO salary with given factors.
   Solution goes here.

   (b) (3 pts) We are considering launching a new product and wish to know whether it will be a success or a failure. We collect data on 20 similar products that were previously launched. For each product we have recorded whether it was a success or failure, price charged for the product, marketing budget, competition price, and ten other variables.
   Solution goes here.

   (c) (3 pts) We are interesting in predicting the % change in the US dollar in relation to the weekly changes in the world stock markets. Hence we collect weekly data for all of 2012. For each week we record the % change in the dollar, the % change in the US market, the % change in the British market, and the % change in the German market.
   Solution goes here.

2. (6 pts) The table below provides a training data set containing six observations, three predictors, and one qualitative response variable.

X_1	X_2	X_3	Y
0	3	0	Red
2	0	0	Red
0	1	3	Red
0	1	2	Green
-1	0	1	Green
1	1	1	Red

   Suppose we wish to use this data set to make a prediction for Y when $X_1 = X_2 = X_3 = 0$ using K-nearest neighbors.

   (a) (2 pts) Compute the Euclidean distance between each observation and the test point, $X_1 = X_2 = X_3 = 0$. Solution goes here.

(b) (2 pts) What is our prediction with $K = 1$? Why?
Solution goes here.

(c) (2 pts) What is our prediction with $K = 3$? Why?
Solution goes here.

3. (12 pts) When the number of features p is large, there tends to be a deterioration in the performance of KNN and other local approaches that perform prediction using only observations that are near the test ob- servation for which a prediction must be made. This phenomenon is known as the curse of dimensionality, and it ties into the fact that non-parametric approaches often perform poorly when p is large.

(a) (2pts) Suppose that we have a set of observations, each with measurements on $p = 1$ feature, X. We assume that X is uniformly (evenly) distributed on [0, 1]. Associated with each observation is a response value. Suppose that we wish to predict a test observation's response using only observations that are within 10% of the range of X closest to that test observation. For instance, in order to predict the response for a test observation with X =0.6, we will use observations in the range [0.55, 0.65]. On average, what fraction of the available observations will we use to make the prediction?
Solution goes here.

(b) (2pts) Now suppose that we have a set of observations, each with measurements on $p = 2$ features, $X1$ and $X2$. We assume that predict a test observation's response using only observations that $(X1, X2)$ are uniformly distributed on $[0, 1] \times [0, 1]$. We wish to are within 10% of the range of $X1$ and within 10% of the range of $X2$ closest to that test observation. For instance, in order to predict the response for a test observation with $X1 = 0.6 and X2 = 0.35$, we will use observations in the range [0.55, 0.65] for $X1$ and in the range [0.3, 0.4] for $X2$. On average, what fraction of the available observations will we use to make the prediction?
Solution goes here.

(c) (2pts) Now suppose that we have a set of observations on $p = 100$ features. Again the observations are uniformly distributed on each feature, and again each feature ranges in value from 0 to 1. We wish to predict a test observation's response using observations within the 10% of each feature's range that is closest to that test observation. What fraction of the available observations will we use to make the prediction?
Solution goes here.

(d) (3pts) Using your answers to parts (a)–(c), argue that a drawback of KNN when p is large is that there are very few training observations "near" any given test observation.
Solution goes here.

(e) (3pts) Now suppose that we wish to make a prediction for a test observation by creating a p-dimensional hypercube centered around the test observation that contains, on average, 10% of the training observations. For p =1, 2, and 100, what is the length of each side of the hypercube? Comment on your answer.
Solution goes here.

4. (6 pts) Supoose you trained a classifier for a spam detection system. The prediction result on the test set is summarized in the following table.

		Predicted class	
		Spam	not Spam
Actual class	Spam	8	2
	not Spam	16	974

Calculate

(a) (2 pts) Accuracy Solution goes here.

(b) (2 pts) Precision Solution goes here.

(c) (2 pts) Recall Solution goes here.

5. (9pts) Again, suppose you trained a classifier for a spam filter. The prediction result on the test set is summarized in the following table. Here, "+" represents spam, and "-" means not spam.

Confidence positive	Correct class
0.95	+
0.85	+
0.8	-
0.7	+
0.55	+
0.45	-
0.4	+
0.3	+
0.2	-
0.1	-

(a) (6pts) Draw a ROC curve based on the above table.
Solution goes here.

(b) (3pts) (Real-world open question) Suppose you want to choose a threshold parameter so that mails with confidence positives above the threshold can be classified as spam. Which value will you choose? Justify your answer based on the ROC curve.
Solution goes here.

6. (8 pts) In this problem, we will walk through a signle step of the gradient descent algorithm for logistic regression. Assume two dimension input. Recap:

$$f(x; w, b) = \sigma(w \cdot x + b)$$

$$\text{Cross entropy loss } L(\hat{y}, y) = -[y \log \hat{y} + (1 - y) \log(1 - \hat{y})]$$

$$\text{The single update step } \theta^{t+1} = \theta^t - \eta \nabla_\theta L(f(x; \theta), y), \text{ where } \theta = [w_1, w_2, b]^T$$

Now given

$$\text{Initial parameters}: w_1 = w_2 = b = 0, (\Rightarrow \theta^0 = [0, 0, 0]))$$

$$\text{Learning rate } \eta = 0.1$$

$$\text{data example}: x = [3, 2], y = 1$$

(a) (4 pts) Compute the first gradient $\nabla_\theta L(f(x; \theta), y)$.
Solution goes here.

(b) (4 pts) Compute the updated parameter vector θ^1 from the single update step.
Solution goes here.

2 Programming (50 pts)

1.

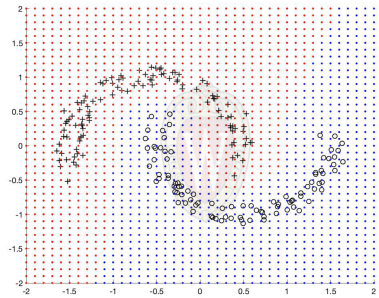

(10 pts) Use the whole D2z.txt as training set. Use Euclidean distance (i.e. $A = I$). Visualize the predictions of 1NN on a 2D grid $[-2 : 0.1 : 2]^2$. That is, you should produce test points whose first feature goes over $-2, -1.9, -1.8, \ldots, 1.9, 2$, so does the second feature independent of the first feature. You should overlay the training set in the plot, just make sure we can tell which points are training, which are grid.

The expected figure looks like this.

Features

Label

Email No.	the	to	ect	and	for	of	a	you	hou	in	...	connevey	jay	valued	lay	infrastructure	military	allowing	ff	dry	Prediction
Email 1	0	0	1	0	0	0	2	0	0	0	...	0	0	0	0	0	0	0	0	0	0
Email 2	8	13	24	6	6	2	102	1	27	18	...	0	0	0	0	0	0	0	1	0	0
Email 3	0	0	1	0	0	0	8	0	0	4	...	0	0	0	0	0	0	0	0	0	0
Email 4	0	5	22	0	5	1	51	2	10	1	...	0	0	0	0	0	0	0	0	0	0
Email 5	7	6	17	1	5	2	57	0	9	3	...	0	0	0	0	0	0	0	1	0	0

Spam filter Now, we will use 'emails.csv' as our dataset. The description is as follows.

- Task: spam detection
- The number of rows: 5000
- The number of features: 3000 (Word frequency in each email)
- The label (y) column name: 'Predictor'
- For a single training/test set split, use Email 1-4000 as the training set, Email 4001-5000 as the test set.
- For 5-fold cross validation, split dataset in the following way.
  - Fold 1, test set: Email 1-1000, training set: the rest (Email 1001-5000)
  - Fold 2, test set: Email 1000-2000, training set: the rest
  - Fold 3, test set: Email 2000-3000, training set: the rest
  - Fold 4, test set: Email 3000-4000, training set: the rest
  - Fold 5, test set: Email 4000-5000, training set: the rest

2. (10 pts) Implement 1NN, Run 5-fold cross validation. Report accuracy, precision, and recall in each fold.

   Solution goes here.

3. (10 pts) Implement logistic regression, Run 5-fold cross validation. Report accuracy, precision, and recall in each fold.

   Solution goes here.

4.

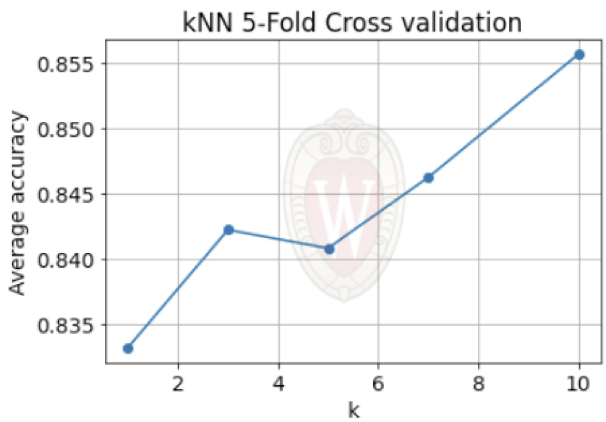

(10 pts) Run 5-fold cross validation with kNN varying k (k=1, 3, 5, 7, 10). Plot the average accuracy versus k, and list the average accuracy of each case.
   Expected figure looks like this.

   Solution goes here.

5.

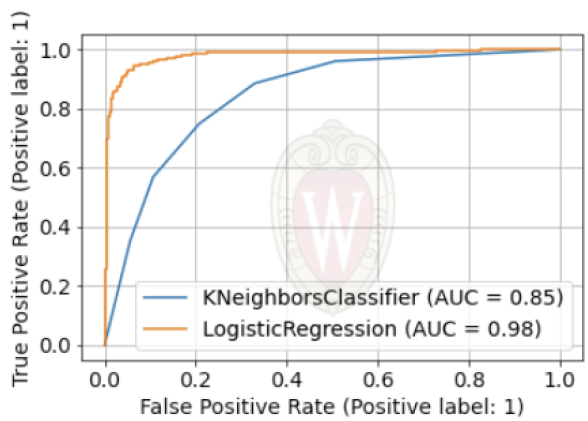

(10 pts) Use a single training/test setting. Train kNN (k=5) and logistic regression on the training set, and draw ROC curves based on the test set.
   Expected figure looks like this. Note that the logistic regression results may differ.

Solution goes here.