CBSE MATH

Made Simple

G. V. V. Sharma

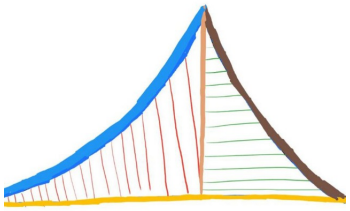

Copyright ©2023 by G. V. V. Sharma.

https://creativecommons.org/licenses/by-sa/3.0/

and

https://www.gnu.org/licenses/fdl-1.3.en.html

Contents

Introduction iii

1 Vectors **1**

1.1 2023 1

1.2 2022 2

2 Linear Forms **13**

2.1 2022 13

3 Intersection of Conics **21**

3.1 2022 21

4 Tangent And Normal **23**

4.1 2022 23

5 Probability **27**

5.1 2023 27

Introduction

This book links high school coordinate geometry to linear algebra and matrix analysis through solved problems.

Chapter 1

Vectors

1.1. 2023

1.1.1 In what ratio, does x-axis divide the line segment joinin the points $\mathbf{A}(3,6)$ and $\mathbf{B}(-12,-3)$?

(a) $1:2$

(b) $1:4$

(c) $4:1$

(d) $2:1$

1.1.2 The distance between the point $(0, 2\sqrt{5})$ and $(-2\sqrt{5}, 0)$ is

(a) $2\sqrt{10}$ units

(b) $4\sqrt{10}$ units

(c) $2\sqrt{20}$ units

(d) 0 units

1.1.3 If $(-5,3)$ and $(5,3)$ are two vetices of an equilateral triangle,then coordinates of the third vertex,given that origin lies inside the triangle

$(take \sqrt{3} = 1.7)$

1.1.4 Show that the points $(-2, 3)$, $(8, 3)$ and $(6, 7)$ are the verices of right-angled triangle

1.1.5 If $\mathbf{Q} = (0, 1)$ is equidistant from $\mathbf{P} = (5, -3)$ and $\mathbf{R} = (x, 6)$, find the value of x.

1.1.6 The distance of the point $(-6, 8)$ from origin is :

(a) 6

(b) -6

(c) 8

(d) 10

1.1.7 The points $(-4, 0)$ $(4, 0)$ and $(0, 3)$ are the vertices of a :

(a) right triangle

(b) isosceles triangle

(c) equilateral triangle

(d) scalene triangle

1.2. 2022

1.2.1. $\overrightarrow{a}$ and $\overrightarrow{b}$ are two unit vectors such that

$$\left|2\overrightarrow{a} + 3\overrightarrow{b}\right| = \left|3\overrightarrow{a} - 2\overrightarrow{b}\right|. \tag{1.2.1.1}$$

Find the angle between $\overrightarrow{a}$ and $\overrightarrow{b}$.

1.2.2. If $\overrightarrow{a}$ and $\overrightarrow{b}$ are two vectors such that

$$\overrightarrow{a} = \hat{i} - \hat{j} + \hat{k} \tag{1.2.2.1}$$

and

$$\overrightarrow{b} = 2\hat{i} - \hat{j} - 3\hat{k} \tag{1.2.2.2}$$

then find the vector $\overrightarrow{c}$, given that

$$\overrightarrow{a} \times \overrightarrow{c} = \overrightarrow{b} \tag{1.2.2.3}$$

and

$$\overrightarrow{a} . \overrightarrow{c} = 4. \tag{1.2.2.4}$$

1.2.3.

$$If \left|\overrightarrow{a} \times \overrightarrow{b}\right|^2 + \left|\overrightarrow{a} . \overrightarrow{b}\right|^2 = 400 \tag{1.2.3.1}$$

and

$$\left|\overrightarrow{b}\right| = 5 \tag{1.2.3.2}$$

find the value of $|\overrightarrow{a}|$.

1.2.4. If

$$\overrightarrow{a} = \hat{i} + \hat{j} + \hat{k}, \overrightarrow{a}.\overrightarrow{b} = 1 \tag{1.2.4.1}$$

and

$$\overrightarrow{a} \times \overrightarrow{b} = \hat{j} - \hat{k} \tag{1.2.4.2}$$

, then find $\left|\overrightarrow{b}\right|$

1.2.5. If

$$|\overrightarrow{a}| = 3, \left|\overrightarrow{b}\right| = 2\sqrt{3} \tag{1.2.5.1}$$

and

$$\overrightarrow{a}.\overrightarrow{b} = 6, \tag{1.2.5.2}$$

then find the value of $\left|\overrightarrow{a} \times \overrightarrow{b}\right|$.

1.2.6. $|\overrightarrow{a}| = 8, \left|\overrightarrow{b}\right| = 3$ and $\overrightarrow{a}.\overrightarrow{b} = 12\sqrt{3}$, then the value of $\left|\overrightarrow{a} \times \overrightarrow{b}\right|$ is

(a) 24

(b) 144

(c) 2

(d) 12

1.2.7. If

$$\overrightarrow{a} = 2\hat{i} + \hat{j} + 3\hat{k}, \hat{b} = -\hat{i} + 2\hat{j} + \hat{k} \tag{1.2.7.1}$$

and

$$\overrightarrow{c} = 3\hat{i} + \hat{j} + 2\hat{k} \tag{1.2.7.2}$$

, then find $\overrightarrow{a}.(\overrightarrow{b} \times \overrightarrow{c})$.

1.2.8. $\overrightarrow{a}$, $\overrightarrow{b}$, $\overrightarrow{c}$ and $\overrightarrow{d}$ are four non-zeros vectors such that $\overrightarrow{a} \times \overrightarrow{b} = \overrightarrow{c} \times \overrightarrow{d}$ and

$$\overrightarrow{a} \times \overrightarrow{c} = 4\overrightarrow{b} \times \overrightarrow{d} \tag{1.2.8.1}$$

, then show that $(\overrightarrow{a} - 2\overrightarrow{d}$ is parallel to$(2\overrightarrow{b} - \overrightarrow{c})$ where

$$\overrightarrow{a} \neq 2\overrightarrow{d}, \overrightarrow{c} \neq 2\overrightarrow{b} \tag{1.2.8.2}$$

1.2.9. If

$$\overrightarrow{a} = \hat{i} + \hat{j} + \hat{k}, \overrightarrow{a}.\overrightarrow{b} = 1 \tag{1.2.9.1}$$

and

$$\overrightarrow{a} \times \overrightarrow{b} = \hat{j} - \hat{k}, \tag{1.2.9.2}$$

then find $\left|\overrightarrow{b}\right|$

1.2.10. If $\overrightarrow{a}$ and $\overrightarrow{b}$ are two vectors such that

$$\left|\overrightarrow{a}+\overrightarrow{b}\right| = \left|\overrightarrow{b}\right|, \tag{1.2.10.1}$$

then prove that $(\overrightarrow{a}+2\overrightarrow{b})$ is perpendicular to $\overrightarrow{a}$.

1.2.11. If $\overrightarrow{a}$ and $\overrightarrow{b}$ are unit vectors and θ is the angle between them , then prove that sin

$$\frac{\theta}{2} = \frac{1}{2}\left|\overrightarrow{a}-\overrightarrow{b}\right| \tag{1.2.11.1}$$

1.2.12. If $\overrightarrow{a}$ and $\overrightarrow{b}$ are two unit vectors such that and θ is the ang le between them, then prove that

$$sin\frac{\theta}{2} = \frac{1}{2}\left|\overrightarrow{a}-\overrightarrow{b}\right| \tag{1.2.12.1}$$

1.2.13. If

$$\overrightarrow{a} = 2\hat{i}+y\hat{j}+\hat{k} \tag{1.2.13.1}$$

and

$$\overrightarrow{b} = \hat{i}+2\hat{j}+3\hat{k} \tag{1.2.13.2}$$

are two vectors for which the vector $(\overrightarrow{a}+\overrightarrow{b})$ is perpendicular to the

vector $(\overrightarrow{a} - \overrightarrow{b})$ then find all the possible values of y.

1.2.14. Write the projection of the vector $(\overrightarrow{b} + \overrightarrow{c})$ on the vector $\overrightarrow{a}$, where

$$\overrightarrow{a} = 2\hat{i} - 2\hat{j} + \hat{k}, \overrightarrow{b} = \hat{i} + 2\hat{j} - 2\hat{k} \tag{1.2.14.1}$$

and

$$\overrightarrow{c} = 2\hat{i} - \hat{j} + 4\hat{k}. \tag{1.2.14.2}$$

1.2.15. If

$$\overrightarrow{a} = 2\hat{i} - \hat{j} + \hat{k}, \overrightarrow{b} = \hat{i} + \hat{j} - 2\hat{k} \tag{1.2.15.1}$$

and

$$\overrightarrow{c} = \hat{i} + 3\hat{j} - \hat{k} \tag{1.2.15.2}$$

and the projection of vector $\overrightarrow{c} + \lambda\overrightarrow{b}$ on vector $\overrightarrow{a}$ is $2\sqrt{6}$, find the value of λ.

1.2.16. If $\overrightarrow{a} = 2\hat{i} + \hat{j} + 3\hat{k}, \hat{b} = -\hat{i} + 2\hat{j} + \hat{k}$ and

$$\overrightarrow{c} = 3\hat{i} + \hat{j} + 2\hat{k} \tag{1.2.16.1}$$

, then find $\overrightarrow{a}.(\overrightarrow{b} \times \overrightarrow{c})$.

1.2.17. If

$$\overrightarrow{a} = 2\hat{i} - \hat{j} + 2\hat{k} \tag{1.2.17.1}$$

and

$$\overrightarrow{b} = 5\hat{i} - 3\hat{j} - 4\hat{k} \tag{1.2.17.2}$$

, then find the ratio $\frac{projection of vector \overrightarrow{a} on vector \overrightarrow{b}}{projection of vector \overrightarrow{b} on vector \overrightarrow{a}}$

1.2.18. Show that the three vectors $2\hat{i} - \hat{j} + \hat{k}, \hat{i} - 3\hat{j} - 5\hat{k}$, and $3\hat{i} - 4\hat{j} - 4\hat{k}$ form the vertices of a right-angled triangle. If $\overrightarrow{a} = 2\hat{i} + 2\hat{j} + 3\hat{k}$, $\overrightarrow{b} = -\hat{i} + 2\hat{j} + \hat{k}$ and

$$\overrightarrow{c} = 3\hat{i} + \hat{j} \tag{1.2.18.1}$$

are such that the vector $(\overrightarrow{a} + \lambda \overrightarrow{b})$ is perpendicular to vector $\overrightarrow{c}$, then find the value of λ.

1.2.19. If $\overrightarrow{a}$, $\overrightarrow{b}$ and $\overrightarrow{c}$ are the position vectors of the points $\mathbf{A}(2, 3, -4)$, $\mathbf{B}(3, -4, -5)$ and $\mathbf{C}(3, 2, -3)$ and respectively, then $\left|\overrightarrow{a} + \overrightarrow{b} + \overrightarrow{c}\right|$ is equal to

(a) $\sqrt{113}$

(b) $\sqrt{185}$

(c) $\sqrt{203}$

(d) $\sqrt{209}$

1.2.20. **A** circle has its center at $(4, 4)$. If one end ofa diameter is $(4, 0)$, then find the coordinates ofother end.

1.2.21. Find the values λ, for which the distance of point $(2, 1, \lambda)$ from plane

$$3x + 5y + 4z = 11 \tag{1.2.21.1}$$

is $2\sqrt{2}$ units.

1.2.22. Find the coordinates of the point where the line through $(3, 4, 1)$ crosses the ZX-plane

1.2.23. Using vectors, find the area of the triangle withvertices $\mathbf{A}(-1, 0, -2)$, $\mathbf{B}(0, 2, 1)$ and $\mathbf{C}(-1, 4, 1)$

1.2.24. Using integration, find the area of triangle region whose vertices are $(2, 0)$, $(4, 5)$ and $(1, 4)$.

1.2.25. The distance between the points $(0, 0)$ and $(a - b, a + b)$ is

(a) $2\sqrt{ab}$

(b) $\sqrt{2a^2 + ab}$

(c) $2\sqrt{a^2 + b^2}$

(d) $\sqrt{2a^2 + 2b^2}$

1.2.26. The value of m which makes the point $(0, 0)$, $(2m, -4)$and $(3, 6)$ collinear, is _____

1.2.27. If a line makes $60°$ and $45°$ angles with the positive directions of X-axis and z-axis respectively, then find the angle that it makes with the

positive direction of y-axis. Hence, write the direct6on cosines of the line.

1.2.28. The Cartesian equation of a line AB is :

$$\frac{2x-1}{12} = \frac{y+2}{2} = \frac{z-3}{3} \tag{1.2.28.1}$$

.

1.2.29. Find the directions cosines of a line parallel to line AB.

1.2.30. Find the direction cosines of a line whose cartesian equation is given as

$$3x + 1 = 6y - 2 = 1 - z. \tag{1.2.30.1}$$

1.2.31. A vector of magnitude 9 units in the direction of the vector $-2\hat{i}-\hat{j}+2\hat{k}$ is _____

1.2.32. The two adajacent sides of a parallelogram are represented by $2\hat{i} - 4\hat{j} - 5\hat{k}$ and $\hat{i} + 2\hat{j} + 3\hat{k}$. Find the unit vectors parallel to its diagonals. Using the diagonal vectors, find the area of the parallelogram also.

1.2.33. The two adjacent sides of a parallelogram are represented by vectors $2\hat{i} - 4\hat{j} + 5\hat{k}$ and $\hat{i} - 2\hat{j} - 3\hat{k}$. Find the unit vector parallel to one of its diagonals. Also,find the area of the parallelogram.

1.2.34. If

$$\overrightarrow{a} = \overrightarrow{i} + 2\overrightarrow{j} + 3\overrightarrow{k} \tag{1.2.34.1}$$

and

$$\overrightarrow{b} = 2\hat{i} + 4\hat{j} - 5\hat{k} \tag{1.2.34.2}$$

represent two adjacent sides of a parallelogram, then find the unit vector parallel to the diagonal of the parallelogram

1.2.35. Find the area of the quadrilateral $ABCD$ whose vertices are $\mathbf{A}(-4,-3)$, $\mathbf{B}(3,-1)$, $\mathbf{C}(0,5)$ and $\mathbf{D}(-4,2)$

1.2.36. If the points $\mathbf{A}(2,0)$, $\mathbf{B}(6,1)$, and $\mathbf{C}(p,q)$ form a triangle of area 12sq. units (positive only) and

$$2p + q = 10, \tag{1.2.36.1}$$

then find the values of p and q.

Chapter 2

Linear Forms

2.1. 2022

2.1.1. Solve the equations $x + 2y = 6$ and $2x - 5y = 12$ graphically.

2.1.2. Solve the following equations for x and y using cross-multiplication method:

$$(ax - by) + (a + 4b) = 0 \tag{2.1.2.1}$$

$$(bx + ay) + (b - 4a) = 0 \tag{2.1.2.2}$$

2.1.3. Find the co-ordinates of the point where the line $\frac{x-3}{-1} = \frac{y+4}{1} = \frac{z+5}{6}$ crosses the plane passing through the points $\left(\frac{7}{2}, 0, 0\right), (0, 7, 0), (0, 0, 7)$.

2.1.4.

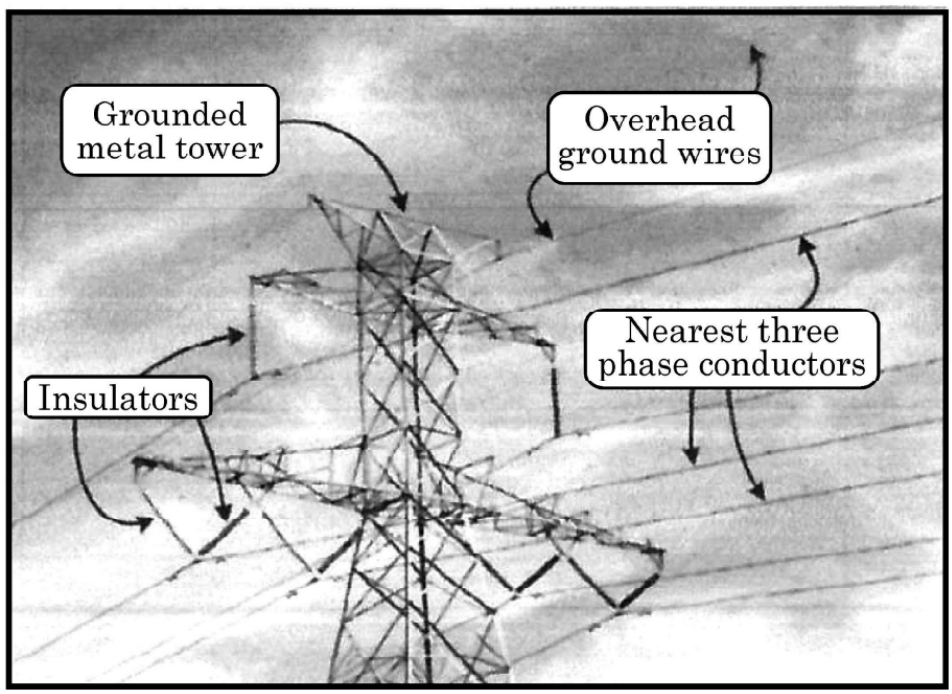

Figure 2.1.4.1: Electrical transmission wires connected to a transmission tower.

Electrical transmission wires which are laid down in winters are stretched tightly to accommodate expansion in summers.

Two such wires in the figure 2.1.4.1 lie along the following lines:

$$l_1 : \frac{x+1}{3} = \frac{y-3}{-2} = \frac{z+2}{-1} \tag{2.1.4.1}$$

$$l_2 : \frac{x}{-1} = \frac{y-7}{3} = \frac{z+7}{-2} \tag{2.1.4.2}$$

Based on the given information, answer the following questions:

(a) Are the l_1 and l_2 coplanar? Justify your answer.

(b) Find the point of intersection of lines l_1 and l_2.

2.1.5. Write the cartesian equation of the line PQ passing through points

P$(2, 2, 1)$ and Q$(5, 1, -2)$. Hence, find the y-coordinate of the point on the line PQ whose z-coordinate is -2.

2.1.6. Find the distance between the lines $x = \frac{y-1}{2} = \frac{z-2}{3}$ and $x + 1 = \frac{y+2}{2} = \frac{z-1}{3}$.

2.1.7. Find the shortest distance between the following lines:

$$\mathbf{r} = 3\hat{i} + 5\hat{j} + 7\hat{k} + \lambda(\hat{i} - 2\hat{j} + \hat{k}) \tag{2.1.7.1}$$

$$\mathbf{r} = (-\hat{i} - \hat{j} - \hat{k}) + \mu(7\hat{i} - 6\hat{j} + \hat{k}) \tag{2.1.7.2}$$

2.1.8.

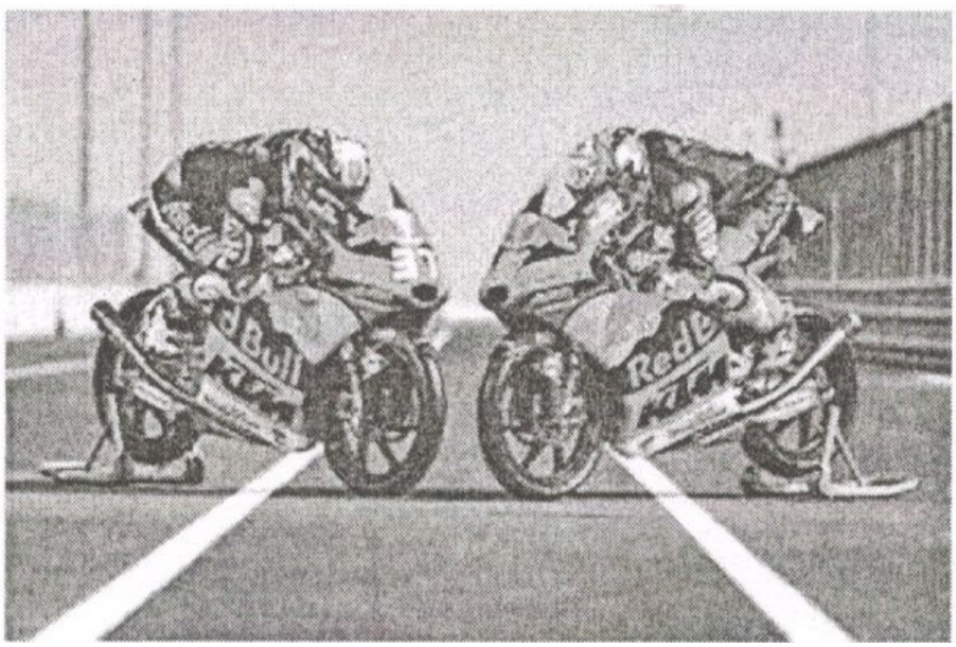

Figure 2.1.8.1: Two motorcycles moving along the road in a straight line.

Two motorcycles A and B are running at a speed more than the allowed speed on the road (as shown in figure 2.1.8.1) represented by the following lines

$$\mathbf{r} = \lambda(\hat{i} + 2\hat{j} - \hat{k}) \tag{2.1.8.1}$$

$$\mathbf{r} = (3\hat{i} + 3\hat{j}) + \mu(2\hat{i} + \hat{j} + \hat{k}) \tag{2.1.8.2}$$

Based on the following information, answer the following questions:

(a) Find the shortest distance between the given lines.

(b) Find a point at which the motorcycles may collide.

2.1.9. Find the shortest distance between the following lines

$$\mathbf{r} = (\lambda + 1)\hat{i} + (\lambda + 4)\hat{j} - (\lambda - 3)\hat{k} \tag{2.1.9.1}$$

$$\mathbf{r} = (3 - \mu)\hat{i} + (2\mu + 2)\hat{j} + (\mu + 6)\hat{k} \tag{2.1.9.2}$$

2.1.10. Find the shortest distance between the following lines and hence write

whether the lines are intersecting or not.

$$\frac{x-1}{2} = \frac{y+1}{3} = z, \frac{x+1}{5} = \frac{y-2}{1}, z = 2 \tag{2.1.10.1}$$

2.1.11. Find the equation of the plane passing through the points $(2, 1, 0), (3, -2, -2)$ and $(1, 1, 7)$. Also, obtain its distance from the origin.

2.1.12. The foot of a perpendicular drawn from the point $(-2, -1, -3)$ on a plane is $(1, -3, 3)$. Find the equation of the plane.

2.1.13. Find the cartesian and the vector equation of a plane which passes through the point $(3, 2, 0)$ and contains the line $\frac{x-3}{1} = \frac{y-6}{5} = \frac{z-4}{4}$.

2.1.14. The distance between the planes $4x-4y+2z+5 = 0$ and $2x-2y+z+6 = 0$ is

(a) $\frac{1}{6}$
(b) $\frac{7}{6}$
(c) $\frac{11}{6}$
(d) $\frac{16}{6}$

2.1.15. Find the equation of the plane through the line of intersection of the planes

$$\mathbf{r} \cdot (\hat{i} + 3\hat{j}) + 6 = 0 \tag{2.1.15.1}$$

$$\mathbf{r} \cdot (3\hat{i} - \hat{j} - 4\hat{k}) = 0 \tag{2.1.15.2}$$

which is at a unit distance from the origin.

2.1.16. If the distance of the point $(1, 1, 1)$ from the plane $x - y + z + \lambda = 0$ is $\frac{5}{\sqrt{3}}$, find the value(s) of λ.

2.1.17. Find the distance of the point $(2, 3, 4)$ measured along the line $\frac{x-4}{3} = \frac{y+5}{6} = \frac{z+1}{2}$ from the plane $3x + 2y + 2z + 5 = 0$.

2.1.18. Find the distance of the point $P(4, 3, 2)$ from the plane determined by the points $A(-1, 6, -5), B(-5, -2, 3)$ and $C(2, 4, -5)$.

2.1.19. The distance of the line

$$\mathbf{r} = (\hat{i} - \hat{j}) + \lambda(\hat{i} + 5\hat{j} + \hat{k}) \tag{2.1.19.1}$$

from the plane

$$\mathbf{r} \cdot (\hat{i} - \hat{j} + 4\hat{k}) = 5 \tag{2.1.19.2}$$

is

(a) $\sqrt{2}$

(b) $\frac{1}{\sqrt{2}}$

(c) $\frac{1}{3\sqrt{2}}$

(d) $\frac{-2}{3\sqrt{2}}$

2.1.20. Find a unit vector perpendicular to each of the vectors $(\mathbf{a} + \mathbf{b})$ and

$(\mathbf{a} - \mathbf{b})$ where

$$\mathbf{a} = \hat{i} + \hat{j} + \hat{k} \tag{2.1.20.1}$$

$$\mathbf{b} = \hat{i} + 2\hat{j} + 3\hat{k} \tag{2.1.20.2}$$

2.1.21. Find the distance of the point $(1, -2, 9)$ from the point of intersection of the line

$$\mathbf{r} = 4\hat{i} + 2\hat{j} + 7\hat{k} + \lambda(3\hat{i} + 4\hat{j} + 2\hat{k}) \tag{2.1.21.1}$$

and the plane

$$\mathbf{r} \cdot (\hat{i} - \hat{j} + \hat{k}) = 10. \tag{2.1.21.2}$$

2.1.22. Find the area bounded by the curves $y = |x - 1|$ and $y = 1$, using integration.

2.1.23. Find the coordinates of the point where the line through $(4, -3, -4)$ and $(3, -2, 2)$ crosses the plane $2x + y + z = 6$.

2.1.24. Fit a straight line trend by the method of least squares and find the trend value for the year 2008 using the data from Table 2.1.24.1:

Table 2.1.24.1: Table showing yearly trend of production of goods in lakh tonnes

Year	Production (in lakh tonnes)
2001	30
2002	35
2003	36
2004	32
2005	37
2006	40

Chapter 3

Intersection of Conics

3.1. 2022

3.1.1. Using integration, find the area of the region enclosed by the curve $y = x^2$, the x-axis and the ordinates $x = -2$ and $x = 1$.

3.1.2. Using integration, find the area of the region enclosed by line $y = \sqrt{3}x$ semi-circle $y = \sqrt{4 - x^2}$ and x-axis in first quadrant.

3.1.3. Using integration, find the area of the smaller region enclosed by the curve $4x^2 + 4y^2 = 9$ and the line $2x + 2y = 3$.

3.1.4. If the area of the regin bounded by the curve $y^2 = 4ax$ and the line $x = 4a$ is $\frac{256}{3}$ sq. units, then using integration, find the value of a, where $a > 0$.

3.1.5. Find the area of the region enclosed by the curves $y^2 = x$, $x = \frac{1}{4}$, $y = 0$ and $x = 1$, using integration.

3.1.6. If the area of the region bounded bythe line $y = mx$ and the curve $x^2 = y$ is $\frac{32}{3}$ sq. units, then find the positive value of m, using integration.

3.1.7. If the area between the curves $x = y^2$ and $x = 4$ is divided into two equal parts by the line $x = a$, then find the value of a, using integration.

3.1.8. Find the area bounded by the ellipse $x^2 + 4y^2 = 16$ and the ordinates $x = 0$ and $x = 2$, using integration.

3.1.9. Find the area of the region $\{(x, y) : x^2 \leq y \leq x\}$, using integration

Chapter 4

Tangent And Normal

4.1. 2022

4.1.1. Draw a circle of radius 2.5 cm. Take a point **P** outside the circle at a distance of 7 cm from the center. Then construct a pair of tangents to the circle from point **P**.

4.1.2. Write the steps of construction for constructing a pair of tangents to a circle of radius 4 cm from a point **P**, at a distance of 7 cm from its center **O**.

4.1.3.

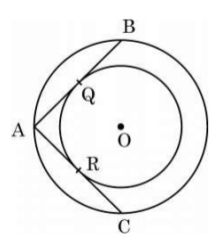

Figure 4.1.3.1: Two concentric circles with **O** as centre

In Figure 4.1.3.1, there are two concentric circles with centre **O**. If ARC and AQB are tangents to the smaller circle from the point **A** lying on the larger circle, find the length of AC, if $AQ = 5$ cm.

4.1.4.

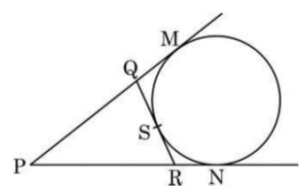

Figure 4.1.4.1: Two tangents are drawn from point **P** to the circle

In Figure 4.1.4.1, if a circle touches the side QR of ΔPQR at **S** and extended sides PQ and PR at **M** and **N**, respectively,

prove that $PM = \frac{1}{2}(PQ + QR + PR)$

4.1.5.

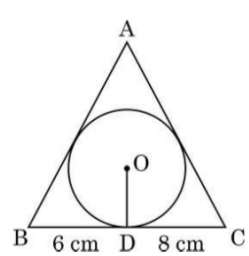

Figure 4.1.5.1: Circle with **O** as center circumscribed in triangle ABC

In Figure 4.1.5.1, a triangle ABC is drawn to circumscribe a circle of radius 4 cm such that the segments BD and DC into which BC is divided by the point of contact **D** are of lengths 6 cm and 8 cm respectively. If the area of ΔABC is 84 cm^2, find the lengths of sides AB and AC.

4.1.6.

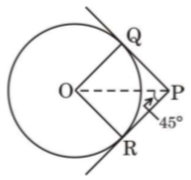

Figure 4.1.6.1: Two tangents drawn from point **P** to a circle whose centre is **O**

In Figure 4.1.6.1, PQ and PR are tangents to the circle centered at **O**. If $\angle OPR = 45°$, then prove that $ORPQ$ is a square.

4.1.7.

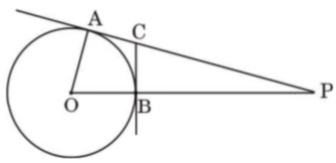

Figure 4.1.7.1: Two tangents drawn from point **C** to a circle whose centre is **O**

In Figure 4.1.7.1, **O** is the centre of a circle of radius 5 cm. PA and BC are tangents to the circle at **A** and **B** respectively. If OP is 13 cm, then find the length of tangents PA and BC.

4.1.8.

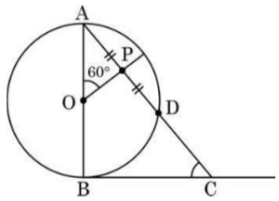

Figure 4.1.8.1: Tangent BC is drawn from point **C** to a circle whose centre is **O**

In Figure 4.1.8.1, AB is diameter of a circle centered at **O**. BC is tangent to the circle at **B**. If OP bisects the chord AD and $\angle AOP = 60°$, then find $m\angle C$.

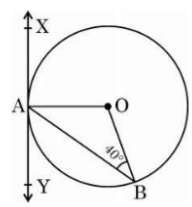

Figure 4.1.9.1: The line XAY is tangent to the circle centered at **O**

4.1.9. In Figure 4.1.9.1, XAY is a tangent to the circle centered at **O**. If $\angle ABO = 60°$,then find $m\angle BAY$ and $m\angle AOB$.

4.1.10. Two concentric circles are of radii 4cm and 3 cm. Find the length of the chord of the larger circle which touches the smaller circle.

4.1.11.

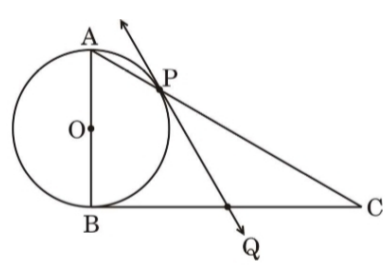

Figure 4.1.11.1: PQ is tangent to the circle centered at **O**. AB is the diameter and $\angle B = 90°$

In Figure 4.1.11.1, a triangle ABC with $\angle B = 90°$ is shown. Taking AB as diameter, a circle has been drawn intersecting AC at point **P**. Prove that the tangent drawn at point **P** bisects BC.

4.1.12. Find the equation of tangent to the curve $y = x^2 + 4x + 1$ at the point $(3, 22)$.

Chapter 5

Probability

5.1. 2023

5.1.1. Probability of happining of an event is denoted by p and probability of non-happening of the event is denoted by q. Relation between p and q is

(a) $p+q=1$

(b) $p=1$, $q=1$

(c) $p=q-1$

(d) $p+q+1=0$

5.1.2. A girl calculates that the probability of her winning the first prize in a lottery is 0.08. If 6000 tickets are sold, how many tickets has she bought ?

(a) 40

(b) 240

(c) 480

(d) 750

5.1.3. In a group of 20 people, 5 can't swim. If one person is selected at random, then the probability that he/sh can swim, is

(a) $\frac{3}{4}$

(b) $\frac{1}{3}$

(c) 1

(d) $\frac{1}{4}$

5.1.4. A bag contain 4 red, 3 blue and 2 yellow balls. One ball is drawn at random from the bag. Find the probability that drawn ball is

(a) red

(b) yellow

5.1.5. A bag contain 100 cards numbered 1 to 100.Acard is drawn at random from the b. What is the probability that the number on the card is a perfect cube ?

(a) $\frac{1}{20}$

(b) $\frac{3}{50}$

(c) $\frac{1}{25}$

(d) $\frac{7}{100}$

5.1.6. If three coins are tossed simultaneously, what is the probability of getting a most one trail ?

(a) $\frac{3}{8}$

(b) $\frac{4}{8}$

(c) $\frac{5}{8}$

(d) $\frac{7}{8}$

5.1.7. Two dics are thrown together. The probability of getting the difference of numbers on their upper faces equals to 3 is :

(a) $\frac{1}{9}$

(b) $\frac{2}{9}$

(c) $\frac{1}{6}$

(d) $\frac{1}{12}$

5.1.8. A card is drawn at random from a well-shuffled pack of 52 cards. The probability that the card drawn is not an ace is :

(a) $\frac{1}{13}$

(b) $\frac{9}{13}$

(c) $\frac{4}{13}$

(d) $\frac{12}{13}$

5.1.9. **Assertion (A) :** The probability that a leap year has 53 Students is $\frac{2}{7}$.

Reason (R) : The probability that a non-leap year has 53 Sundays is $\frac{5}{7}$.

(a) Both Assertion (A) and Reason (R) are true and Reason (R) is the correct explanation of Assertion (A).

(b) Both Assertion (A) and Reason (R) are true and Reason (R) is not the correct explanation of Assertion (A).

(c) Assertion (A) is true but Reason (R) is false.

(d) Assertion (A) is false but Reason (R) is true.