Understanding Addition and Subtraction: End-of-Unit Assessment

1.

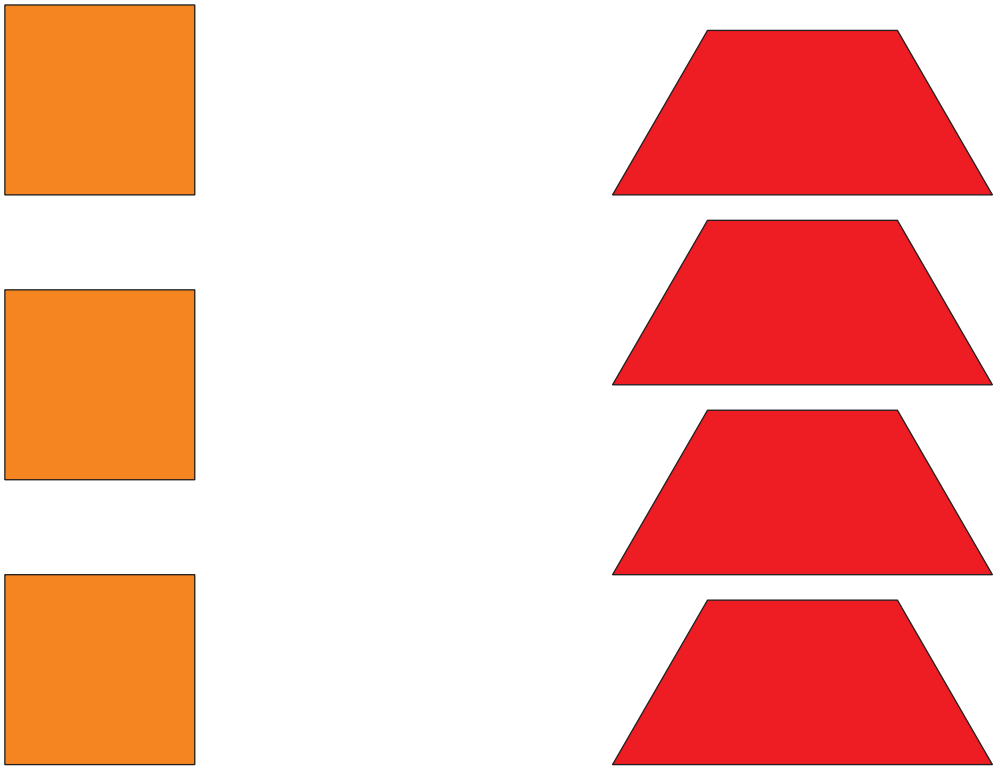

How many shapes are there?

_____

- - - - - - - - - - - - - - - - - -

_____

CC BY 2021 Illustrative Mathematics®

2. There are 3 stickers on the book.
   Then Jada puts 2 more stickers on the book.
   How many stickers are on the book now?

   Show your thinking using drawings, numbers, words, or objects.

_____

- - - - - - - - - - - - - - - - - -

_____

CC BY 2021 Illustrative Mathematics®

3. There are 6 kids playing in the park.
   2 of the kids leave the park to go home.
   How many kids are playing in the park now?

   Show your thinking using drawings, numbers, words, or objects.

CC BY 2021 Illustrative Mathematics®

4. Draw a line to match each picture with the expression it shows.

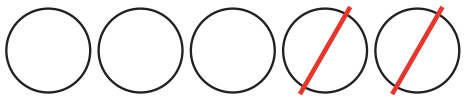

$3 + 4$

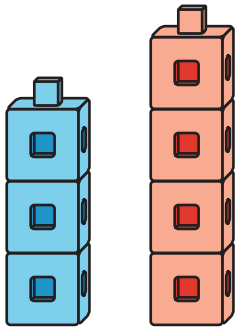

$5 + 3$

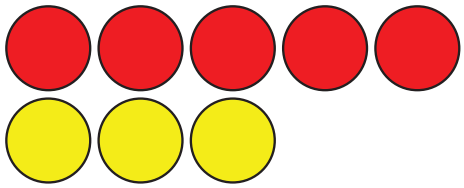

$5 - 2$

CC BY 2021 Illustrative Mathematics®

5. Write the value of each expression.

a. $2 + 3$ _____

b. $8 - 1$ _____

c. $3 + 0$ _____

CC BY 2021 Illustrative Mathematics®