Aptitude Test- Kinben Innovation Pvt. Ltd.

1

Name? *

Abhishek Gautam

2

Email ID? *

abhishek.gautam_me19@gla.ac.in

3

Mobile Number *

7078776190

4

if x-y + z = 19 , y + z =20 , x-z=3 , find d value of x+4y-5z

- A) 22
- B) 38
- C) 17
- D) None

5

What is the fourth proportional of 0.006, 1.2 & 6/25?

- A) 36
- B) 48
- C) 4.8
- D) 3.6

6

There were two candidates in an election. Winner candidate received 62% of votes and won the election by 288 votes. Find the number of votes casted to the winning candidate?

- A) 456
- B) 744
- C) 912
- D)1200

7

Find the greatest number which will divide 25, 73 and 97 as so to leave the same remainder in each case?

- A) 12
- B) 18
- C) 24
- D) 32

8

A and B can do a piece of work in 12 days and 16 days respectively. Both work for 3 days and then A goes away. Find how long will B take to complete the remaining work?

- ( ) A) 15 Days
- ( ) B) 12 Days
- ( ) C) 10 Days
- (•) D) 9 Days

9

If population of certain city increases at the rate of 5%. If population in 1981was 138915, then population in 1978 was? *

- (•) A) 1,20,000
- ( ) B) 1,10,000
- ( ) C) 1,00,000
- ( ) D) 90,000

10

Express a speed of 36 kmph in meters per second? *

- (●) A) 10 MPS
- ( ) B) 12 MPS
- ( ) C) 14 MPS
- ( ) D) 17 MPS

11

Three persons invested Rs.9000 in a joint business. The second person invested Rs.1000 more than the first and the third Rs.1000 more than second. After two years, they gained Rs.5400. How much third person will get?

- (●) A) 2400
- ( ) B) 3600
- ( ) C) 2850
- ( ) D) 2000

12

The speed of a train is 90 kmph. What is the distance covered by it in 10minutes?

- A) 15 KMPH
- B) 12KMPH
- C) 10 KMPH
- D) 5KMPH

13

A car covers a distance of 624 km in 6 ½ hours. Find its speed?

- A) 104 kmph
- B) 140 KMPH
- C) 104 MPH
- D) 10.4 KMPH

14

A can do a piece of work in 40 days; B can do the same in 30 days. A started alone but left the work after 10 days, then B worked at it for 10 days. C finished the remaining work in 10 days. C alone can do the whole work in?

- (●) A) 24 Days
- ( ) B) 30 Days
- ( ) C) 44 Days
- ( ) D) 1/2 Days

15

A and B rent a pasture for 10 months. A put in 80 cows for 7 months. How many can B put in for the remaining 3 months, if he pays half as much again as A?

- ( ) A) 120
- ( ) B) 180
- ( ) C) 200
- (●) D) 280

16

A man purchased 3 blankets @ Rs.100 each, 5 blankets @ Rs.150 each and two blankets at a certain rate which is now slipped off from his memory. But he remembers that the average price of the blankets was Rs.150. Find the unknown rate of two blankets?

- A) 150
- B) 225
- C) 250
- D) None

17

Sidney is older than Rachel. Rachel and Beatrice are both older than Tina. Elena is not the youngest.

Who is the youngest of the five?

- A) Rachel
- B) Tina
- C) Elena
- D) Cannot Say

18

A man spends 10% of his income in house rent, 20% of the rest on his children's education, 25% of the rest miscellaneous causes. If he now possess Rs.1944 then his income is?

- (●) A) 3600 Rs.
- ( ) B) 4000 Rs.
- ( ) 4500 Rs.
- ( ) D) 3000 Rs.

19

Find the greatest number which is such that when 697, 909 and 1227 are divided by it, the remainders are all the same?

- ( ) A) 53
- ( ) B) 112
- ( ) C) 108
- (●) D) 106

20

A and B rent a pasture for 10 months. A put in 80 cows for 7 months. How many can B put in for the remaining 3 months, if he pays half as much again as A?

- A) 120
- B) 180
- C) 200
- D) 280

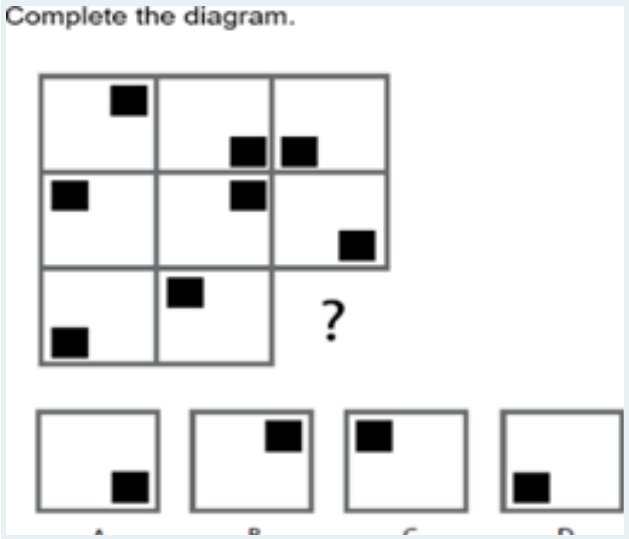

21

Complete the diagram & write down the correct answer.

B

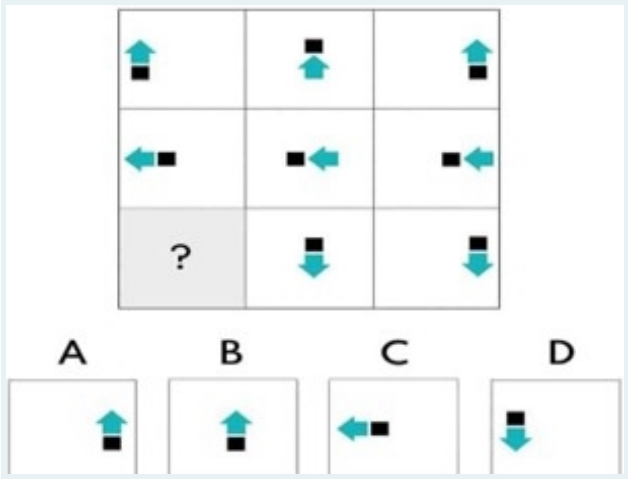

22

17. Which of the given shapes would complete the sequence?

D

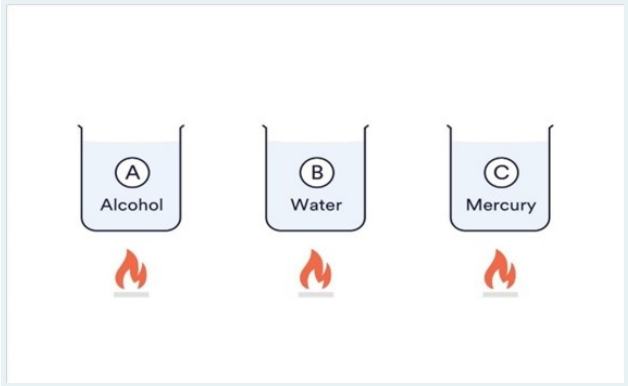

23

Which of the following liquids would boil the quickest?

- ( ) A) Alcohol
- ( ) B) Water
- (•) C) Mercury

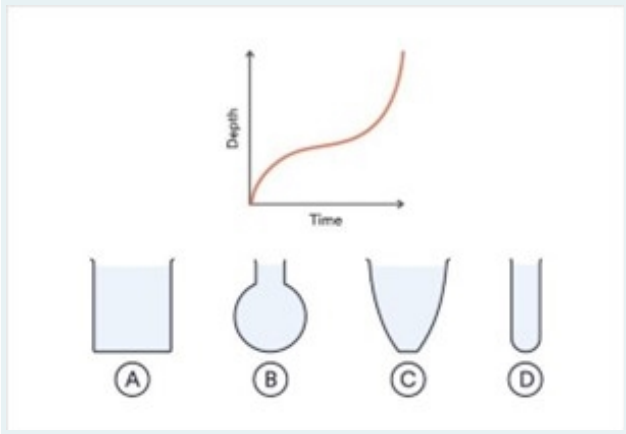

24

Which Container is being represented in this graph as it is filled with Water?

- A) Container A
- B) Container B
- C) Container C
- D) Container D

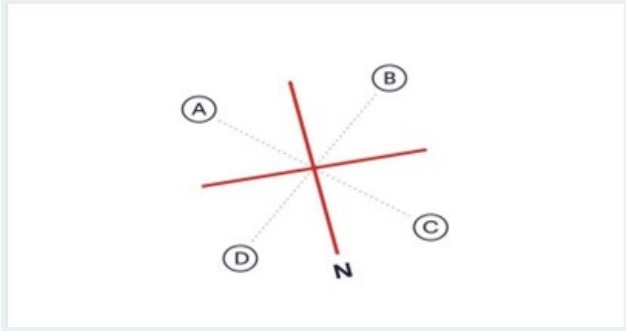

25

Which Letter Represents north-east?

- A
- B
- C
- D

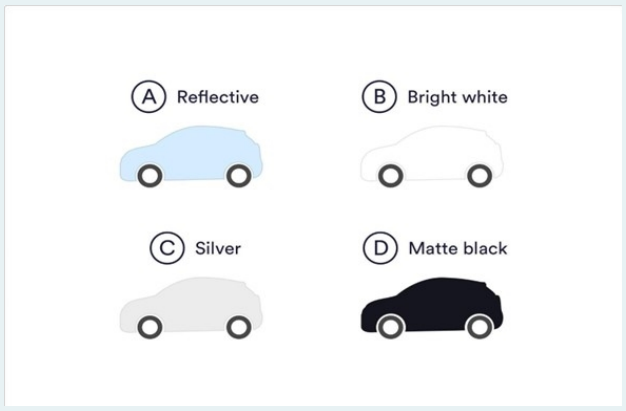

26

What colour car should you avoid if you don't want it to overheat quickly on a sunny day?

- A
- B
- C
- D

27

What is the probability that a chosen number is a perfect cube if it is chosen at random from the set {1, 2, 3..., 100}?

- A)1/25
- B) 1/2
- C) 4/13
- D) 1/10

28

By working 5 hours/day, 4 waiters can serve 250 dishes in 8 days. 2 waiters would require how many hours/day to serve 500 dishes in 20 days?

- (●) A) 8 hrs/Day
- ( ) B) 6 hrs/Day
- ( ) C) 7 hrs/Day
- ( ) D) 9 hrs/Day

29

What percent is 2 minutes 24 seconds of an hour?

- ( ) A) 8%
- (●) B) 4%
- ( ) C) 2%
- ( ) D) 6%

30

In the below question, a pair of words is given followed by 4 pairs of words as alternatives. Pick the pair in which the words present the same relationship to each other as the words of the given pair:

A)Embarrass: Humiliate

- A)Embezzle: Peculate
- B)Annoy: Exasperate
- C)Gamble: Investment
- D)Enquire: Ask

31

In below mentioned questions, there is a relationship between given words on one side of: : and another word on another side of: : . Find another word that has the same relation with the words in the given pair bear.

Snake: Fang : : Bee: ?

- A) Honey
- B) Humming
- C) Wax
- D) Sting

32

In below mentioned question, there is a relationship between given words on one side of: : and another word on another side of: : . Find another word that has the same relation with the words in the given pair bear.

Scribble: Write: : Stammer : ?

- A) Walk
- B) Play
- C) Speak
- D) Dance

33

Choose the correct word from given four alternatives that fits well in the blank and shows the same relationship as shown by the first two words:
Q) Candid is to indirect as honest is to _____

- A) Frank
- B) Wicked
- C) Truthful
- D) Untruthful

34

Two numbers are 30% and 37% are less than a third number .How much percent is the second number less than the first?

- A) 15%
- B) 12%
- C) 10%
- D) 5%

35

HCF and LCM two numbers are 12 and 396 respectively. If one of the numbers is 36, then the other number is?

- A) 36
- B) 66
- C) 132
- D) 264

This content is created by the owner of the form. The data you submit will be sent to the form owner. Microsoft is not responsible for the privacy or security practices of its customers, including those of this form owner. Never give out your password.

Powered by Microsoft Forms |
The owner of this form has not provided a privacy statement as to how they will use your response data. Do not provide personal or sensitive information.
| Terms of use