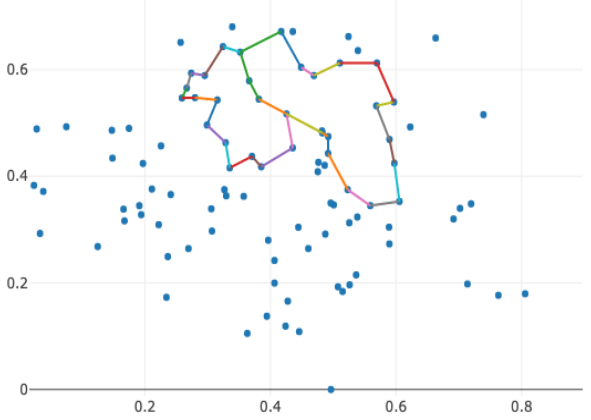

Original

$L_{E-Unif} = 33$
$L_{E-Len} = 1.695$
$L_{Area} = 0.058$

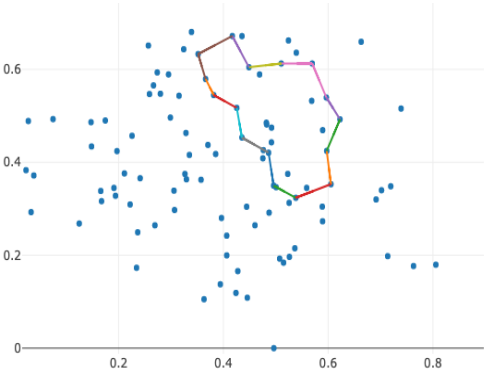

Edge^{NI}_{Unif}

$L_{E-Unif} = 16$
$L_{E-Len} = 1.003$
$L_{Area} = 0.050$

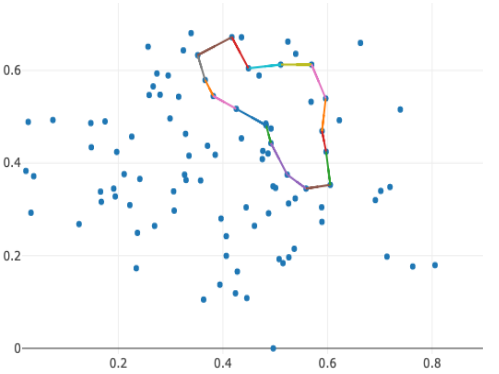

Edge^{NI}_{Len}

$L_{E-Unif} = 16$
$L_{E-Len} = 0.958$
$L_{Area} = 0.040$

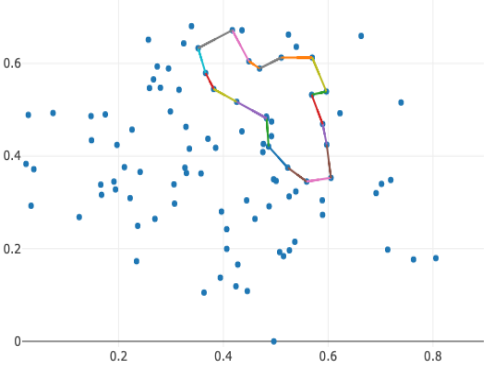

$\text{Triangle}^{NI}_{Unif}$

$L_{E-Unif} = 18$
$L_{E-Len} = 0.999$
$L_{T-Unif} = 16$
$L_{Area} = 0.039$

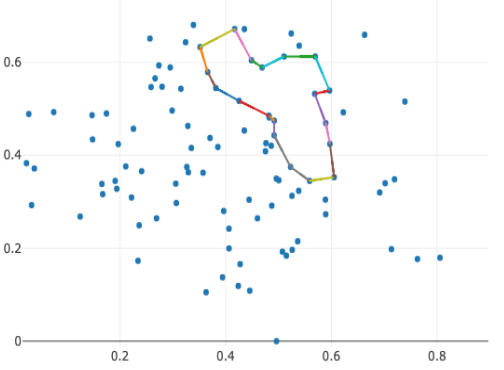

$\text{Triangle}^{NI}_{Area}$

$L_{E-Unif} = 19$
$L_{E-Len} = 0.998$
$L_{T-Unif} = 17$
$L_{Area} = 0.038$