# Combined Graduate Level Examination Tier II 2022

| | |
|---|---|
| Roll Number | 8601034081 |
| Candidate Name | CHANGA TEJA DEEP |
| Venue Name | iON Digital Zone iDZ 1 Moula Ali |
| Exam Date | 02/03/2023 |
| Exam Time | 9:00 AM - 12:00 PM |
| Subject | CGLE 2022 Tier II Paper I |

Section : **Mathematical Abilities**

**Q.1 A circle touches all four sides of a quadrilateral ABCD. If AB = 18 cm, BC = 21 cm and AD = 15 cm, then length CD is:**

**Ans**
✗ 1. 12 cm
✗ 2. 16 cm
✗ 3. 14 cm
✓ 4. 18 cm

Question ID : **264330121661**
Status : **Answered**
Chosen Option : **4**

**Q.2 The ratio of the incomes of two employees is 7 : 4, and the ratio of their expenditures is 3 : 1. If each of them manages to save ₹4,800 per month, find the sum of their monthly incomes (in ₹).**

**Ans**
✗ 1. 20120
✗ 2. 21150
✗ 3. 18150
✓ 4. 21120

Question ID : **264330121745**
Status : **Answered**
Chosen Option : **4**

**Q.3 A,B, C are three points such that AB = 9 cm, BC = 11 cm and AC = 20 cm. The number of circles passing through points A,B,C is:**

**Ans**
✗ 1. 1
✗ 2. 2
✗ 3. 3
✓ 4. 0

Question ID : **264330126437**
Status : **Answered**
Chosen Option : **4**

**Q.4 The product of the two numbers is 1500 and their HCF is 10. The number of such possible pairs is/are:**

**Ans**
✗ 1. 1
✓ 2. 2
✗ 3. 4
✗ 4. 3

Question ID : **26433090276**
Status : **Marked For Review**
Chosen Option : **2**

**Q.5** **Two numbers are, respectively, 10% and 25% more than the third number. The ratio of the two numbers is:**

**Ans**
✔ 1. 22 : 25
✘ 2. 18 : 25
✘ 3. 23 : 25
✘ 4. 19 : 25

Question ID : **26433056318**
Status : **Answered**
Chosen Option : **1**

**Q.6** **Find the value of given expression.**
**30 – [40 – {56 – (25 – 13 – 12)}]**

**Ans**
✘ 1. 14
✔ 2. 46
✘ 3. 22
✘ 4. 38

Question ID : **264330122828**
Status : **Answered**
Chosen Option : **2**

**Q.7** **A rectangular park is 120 m long and 104 m wide. A 1-m wide path runs along the boundary of the park, remaining completely inside the park area. Thus, the outside edges of the path run along the boundary wall of the park. The inside edges of the path are marked with a white line of negligible thickness. If it costs ₹2.50 to mark each metre with the white line, then how much would it cost (in ₹) to fully mark the inside edges of the path?**

**Ans**
✔ 1. 1100
✘ 2. 1080
✘ 3. 1120
✘ 4. 1090

Question ID : **264330122873**
Status : **Answered**
Chosen Option : **1**

**Q.8** **A bike is sold for ₹87,500 by allowing a discount of 44% on its marked price. The marked price (in ₹) of the bike is:**

**Ans**
✔ 1. 1,56,250
✘ 2. 1,55,500
✘ 3. 1,56,100
✘ 4. 1,58,225

Question ID : **264330121708**
Status : **Answered**
Chosen Option : **1**

**Q.9** If $\frac{1}{x} + x = 4$, then find $\frac{1}{x^2} + x^2$.

**Ans**
✗ 1. 7
✗ 2. 15
✓ 3. 14
✗ 4. 5

Question ID : **26433074357**
Status : **Answered**
Chosen Option : **3**

**Q.10 If radius of a sphere is decreased by 48%, then by what percent does its surface area decrease?**

**Ans**
✗ 1. 78.98%
✗ 2. 86.26%
✓ 3. 72.96%
✗ 4. 82.91%

Question ID : **264330121658**
Status : **Answered**
Chosen Option : **3**

**Q.11 There are three taps of diameter 2 cm, 3 cm and 4 cm, respectively. The ratio of the water flowing through them is equal to the ratio of the square of their diameters. The biggest tap can fill an empty tank alone in 81 min. If all the taps are opened simultaneously, then how long will the tank take (in min) to be filled?**

**Ans**
✓ 1. $44\frac{20}{29}$
✗ 2. $54\frac{20}{29}$
✗ 3. $34\frac{20}{29}$
✗ 4. $64\frac{20}{29}$

Question ID : **264330122816**
Status : **Answered**
Chosen Option : **1**

**Q.12 Find the average of the cubes of the first five natural numbers.**

**Ans**
✓ 1. 45
✗ 2. 35
✗ 3. 50
✗ 4. 40

Question ID : **26433073075**
Status : **Answered**
Chosen Option : **1**

**Q.13 The difference of simple interest from two banks on ₹8,000 in 3 years is ₹800. If the rate of interest per annum in two banks are R1 and R2, then what is the value of R1 - R2? (Where R1 > R2)**

**Ans**

✗ 1. $5\frac{1}{3}\%$

✗ 2. $2\frac{1}{3}\%$

✗ 3. $1\frac{1}{3}\%$

✓ 4. $3\frac{1}{3}\%$

Question ID : **264330121648**
Status : **Answered**
Chosen Option : **4**

**Q.14 40 litres of milk are kept in a container. 4 litres of milk were removed from this container and replaced with water. This procedure was performed two more times. How much milk does the container now hold?**

**Ans**

✗ 1. 30 litres

✓ 2. 29.16 litres

✗ 3. 32 litres

✗ 4. 34.23 litres

Question ID : **26433057120**
Status : **Answered**
Chosen Option : **2**

**Q.15 A basket contains 350 eggs. If 12% of the eggs are rotten, how many eggs are good enough to be sold?**

**Ans**

✗ 1. 408

✗ 2. 410

✓ 3. 308

✗ 4. 310

Question ID : **26433066357**
Status : **Answered**
Chosen Option : **3**

**Q.16 A, B and C did certain investments and the ratio of their time periods is 3 : 2 : 7 respectively. Ratio of the profits of A, B and C is 4 : 3 : 14 respectively. What is the ratio of the investments of A, B and C?**

**Ans**

✗ 1. 7:9:11

✓ 2. 8:9:12

✗ 3. 2:3:11

✗ 4. 1:3:4

Question ID : **264330121715**
Status : **Answered**
Chosen Option : **2**

**Q.17** **If interest be compounded half-yearly, then find the compound interest on ₹8,000 at the rate of 20% per annum for 1 year.**

**Ans**
✔ 1. ₹1,680
✘ 2. ₹1,690
✘ 3. ₹1,685
✘ 4. ₹1,675

Question ID : **264330126383**
Status : **Answered**
Chosen Option : **1**

**Q.18** **A man can row 10 km/h in still water. When the river is running at a speed of 4.5 km/h, then it takes him 2 h to row to a place and comes back to the initial point . How far is the place (in km) (rounded off to two decimal places)?**

**Ans**
✘ 1. 8.98
✘ 2. 5.50
✘ 3. 6.25
✔ 4. 7.98

Question ID : **264330121725**
Status : **Answered**
Chosen Option : **4**

**Q.19** **Evaluate the following.**
**sin 25° sin 65° – cos 25° cos 65°.**

**Ans**
✔ 1. 0
✘ 2. 40
✘ 3. 4
✘ 4. 1

Question ID : **264330126427**
Status : **Answered**
Chosen Option : **1**

**Q.20** **A man buys a machine for Rs.5,000. After one year, he sells it for Rs.6000. After two years, again he buys the same machine at Rs.8,000 and sells it for Rs.10,000. Find his overall profit percentage for both the transactions.**

**Ans**
✔ 1. 23.08%
✘ 2. 15.23%
✘ 3. 20.23%
✘ 4. 18.75%

Question ID : **26433058403**
Status : **Not Answered**
Chosen Option : **--**

**Q.21** If $\tan(A+B)=\sqrt{3}$ and $\tan(A-B)=\frac{1}{\sqrt{3}}$; $0^\circ<(A+B)<90^\circ$; $A>B$, then the values of A and B are _____, respectively.

**Ans**
✘ 1. 60° and 30°
✔ 2. 45° and 15°
✘ 3. 30° and 30°
✘ 4. 15° and 45°

Question ID : **264330126431**
Status : **Answered**
Chosen Option : **2**

**Q.22** **In ΔPQR,PQ=QR and O is an interior point of ΔPQR such that ∠OPR=∠ORP.**
**Consider the following statements:**
**(i) ΔPOR is an isosceles triangle.**
**(ii) O is the centroid of ΔPQR.**
**(iii) ΔPQO is congruent to ΔRQO.**
**Which of the above statements are correct?**

**Ans**
✗ 1. Only (ii)
✓ 2. Only (i) and (iii)
✗ 3. Only (i) and (ii)
✗ 4. Only (ii) and (iii)

Question ID : **264330121758**
Status : **Answered**
Chosen Option : **2**

**Q.23** **For what value of m will the system of equations 17x+my+102=0 and 23x+299y+138=0 have infinite number of solutions?**

**Ans**
✓ 1. 221
✗ 2. 223
✗ 3. 219
✗ 4. 220

Question ID : **264330121748**
Status : **Answered**
Chosen Option : **1**

**Q.24** **The number 5769116 is divisible by which of the following numbers?**

**Ans**
✓ 1. 4
✗ 2. 12
✗ 3. 5
✗ 4. 8

Question ID : **264330126419**
Status : **Answered**
Chosen Option : **1**

**Q.25** **A glass jar contains 6 white, 8 black, 4 red and 3 blue marbles. If a single marble is chosen at random from the jar, what is the probability that it is black or blue?**

**Ans**
✗ 1. $\frac{1}{7}$
✓ 2. $\frac{11}{21}$
✗ 3. $\frac{8}{21}$
✗ 4. $\frac{5}{21}$

Question ID : **264330121737**
Status : **Answered**
Chosen Option : **2**

**Q.26 The arithmetic mean of the following data is _____.**
**23, 17,20,19,21**

**Ans**
✗ 1. 23
✗ 2. 19
✓ 3. 20
✗ 4. 21

Question ID : **264330126395**
Status : **Answered**
Chosen Option : **3**

**Q.27 Find the value of the given expression.**

$$\sqrt{8+\sqrt{1681}}$$

**Ans**
✗ 1. 4
✗ 2. 6
✓ 3. 7
✗ 4. 5

Question ID : **264330121642**
Status : **Answered**
Chosen Option : **3**

**Q.28** Find the mode for the given distribution (rounded off to two decimal places).

| Class Interval | 5 – 10 | 10 – 15 | 15 – 20 | 20 – 25 | 25 – 30 | 30 – 35 |
|---|---|---|---|---|---|---|
| Frequency | 8 | 7 | 6 | 9 | 11 | 10 |

**Ans**
✓ 1. 28.33
✗ 2. 40.25
✗ 3. 35.25
✗ 4. 30.33

Question ID : **264330121734**
Status : **Not Answered**
Chosen Option : **--**

**Q.29** What is the volume of the largest sphere that can be carved out of a wooden cube of sides 21 cm? ($\pi = \frac{22}{7}$)

**Ans**
✗ 1. 5821 $cm^3$
✗ 2. 6858 $cm^3$
✓ 3. 4851 $cm^3$
✗ 4. 3851 $cm^3$

Question ID : **264330123009**
Status : **Answered**
Chosen Option : **3**

**Q.30** Two ships are on the opposite of a light house such that all three of them are collinear. The angles of depression of the two ships from the top of the light house are 30° and 60°. If the ships are $230\sqrt{3}$ m apart, then find the height of the light house (in m).

**Ans**
✗ 1. 180.5
✗ 2. 175.4
✗ 3. 165.2
✓ 4. 172.5

Question ID : **264330122824**
Status : **Not Answered**
Chosen Option : **--**

Section : **Reasoning and General Intelligence**

**Q.1 Three Statements are given followed by four conclusions numbered 1, 2, 3,and 4. Assuming the statements to be true, even if they seem to be at variance with commonly known facts, decide which of the conclusions logically does NOT follow(s) from the statements.**
**Statements:**
**All P are G.**
**Some G are B.**
**All B are C.**
**Conclusions:**
**1) All P being C is a possibility.**
**2) Some P are B.**
**3) Some C are G.**
**4) Some G are P.**

**Ans**
✗ 1. Only 3 does not follow.
✓ 2. Only 2 does not follow.
✗ 3. Only 1 does not follow.
✗ 4. Only 4 does not follow.

Question ID : **26433069182**
Status : **Marked For Review**
Chosen Option : **2**

**Q.2 All 32 students in a class are standing in a row facing north. Akash is 12th from the right end while Priya is 18th from the left end. How many people are standing between Akash and Priya?**

**Ans**
✗ 1. Five
✓ 2. Two
✗ 3. Three
✗ 4. Four

Question ID : **264330121142**
Status : **Marked For Review**
Chosen Option : **4**

**Q.3** **'A # B' means 'A is the brother of B'.**
**'A @ B' means 'A is the daughter of B'.**
**'A & B' means 'A is the husband of B'.**
**'A % B' means 'A is the wife of B'.**
**If W % D # G @ B & M @ I, then how is D related to M?**

**Ans**
✗ 1. Grandson
✗ 2. Father's father
✗ 3. Father
✓ 4. Son

Question ID : **264330126292**
Status : **Answered**
Chosen Option : **4**

**Q.4** **Three of the following words are alike in some manner and hence form a group. Which word does NOT belong to that group? (The words must be considered as meaningful English words and must not be grouped based on the number of letters/number of consonants/vowels in the word)**

**Ans**
✗ 1. PowerPoint
✗ 2. Word
✗ 3. Excel
✓ 4. Keynote

Question ID : **26433065633**
Status : **Answered**
Chosen Option : **4**

**Q.5**

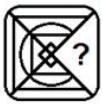

Select the figure from the options that can replace the question mark (?) and complete the pattern.

**Ans**
✗ 1. 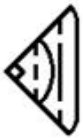
✗ 2. 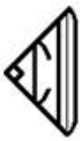
✗ 3. 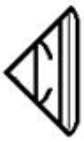
✓ 4. 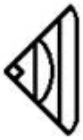

Question ID : **26433068218**
Status : **Answered**
Chosen Option : **4**

**Q.6 Select the number from among the given options that can replace the question mark (?) in the following series.**
**58, 179, ?, 492, 688**

**Ans**
✗ 1. 300
✓ 2. 323
✗ 3. 313
✗ 4. 269

Question ID : **26433074538**
Status : **Marked For Review**
Chosen Option : **2**

**Q.7**

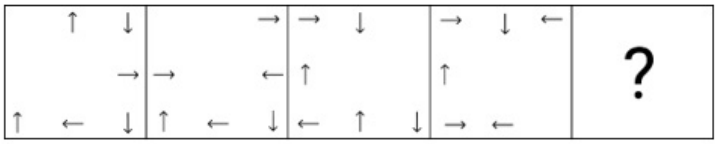

Select the figure from among the given options that can replace the question mark (?) in the following series.

**Ans**
✓ 1.
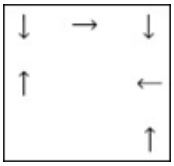
✗ 2.
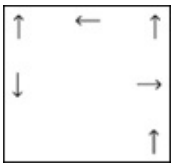
✗ 3.
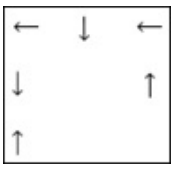
✗ 4.
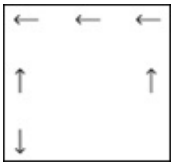

Question ID : **264330101258**
Status : **Not Answered**
Chosen Option : **--**

**Q.8 Select the option that represents the letters that, when placed from left to right in the following blanks, will complete the letter-series.**
**Q W _ R T Q _ F R _ Q W _ _ T _ _ H R T**

**Ans**
✗ 1. E X T G R Q X
✓ 2. E W T G R Q W
✗ 3. E W T H S Q W
✗ 4. F W T G R Q X

Question ID : **264330126276**
Status : **Answered**
Chosen Option : **2**

**Q.9** **Given below is a question followed by two statements I and II. Read both the statements carefully to decide which one of them is sufficient to answer the question.**
**Six people - K, M, N, P, Q and R are sitting around a circular table facing the centre.**
**Who sits to the immediate right of K?**
**(I) K sits third to the left of M. Only one person sits between K and N. R sits to the immediate left of N.**
**(II) K sits second to the right of Q. Only two people sit between K and M. P sits second to the left of R.**

**Ans**

✔ 1. Either data in statement I or statement II is sufficient to answer the question.

✘ 2. Data in statement I alone is sufficient to answer the question while data in statement II is not.

✘ 3. Data in statements I and II together are sufficient to answer the question.

✘ 4. Data in statement II alone is sufficient to answer the question while data in statement I is not.

Question ID : **264330121435**
Status : **Marked For Review**
Chosen Option : **2**

**Q.10**

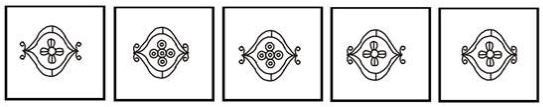

Out of the following five figures, four are alike in some manner and one differs from these in that manner. Select the odd figure.

**Ans**

✘ 1.

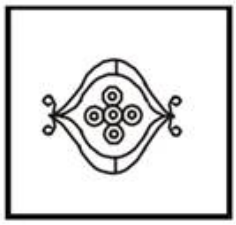

✔ 2.

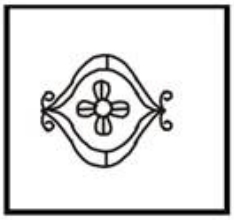

✘ 3.

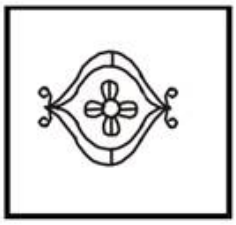

✘ 4.

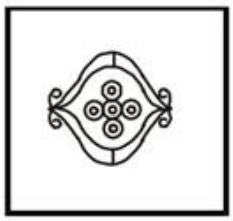

Question ID : **264330128895**
Status : **Answered**
Chosen Option : **2**

**Q.11 In a certain code language, 'PAINT' is written as '80' and 'DROP' is written as '59'. How will 'MARKET' be written in that language?**

**Ans**
✔ 1. 100
✘ 2. 95
✘ 3. 90
✘ 4. 85

Question ID : **264330126266**
Status : **Not Answered**
Chosen Option : **--**

**Q.12 Six friends A, B, C, D, E and F are standing in a circle facing the centre. B is between F and C, A is between E and D, and F is to the immediate left of D. Who is between A and F?**

**Ans**
✘ 1. E
✘ 2. B
✘ 3. C
✔ 4. D

Question ID : **26433081996**
Status : **Answered**
Chosen Option : **4**

**Q.13 In a certain language, the word CLOCK is written as 4 – 13 – 17 – 4 – 12. How will you write PHONE in the same language?**

**Ans**
✘ 1. 16 – 9 – 15 – 16 – 5
✘ 2. 17 – 9 – 16 – 17 – 6
✘ 3. 17 – 10 – 16 – 15 – 6
✔ 4. 17 – 9 – 17 – 15 – 6

Question ID : **26433078842**
Status : **Answered**
Chosen Option : **4**

**Q.14**

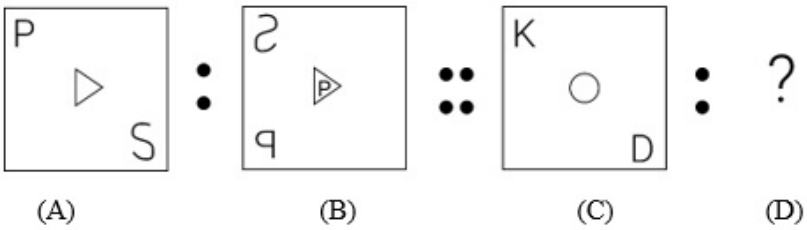

**Figure A is related to B in a certain pattern. Following the same pattern, figure C is related to D. Study the pattern and select the figure which should be placed in place of D.**

**Ans**

✗ 1.

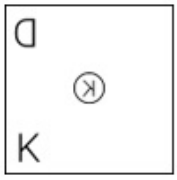

✗ 2.

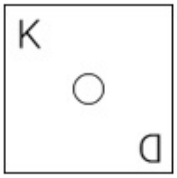

✗ 3.

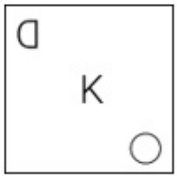

✓ 4.

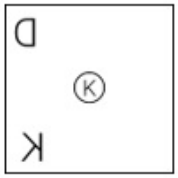

Question ID : **264330121471**
Status : **Answered**
Chosen Option : **4**

**Q.15 If + means −, − means ×, × means ÷, and ÷ means +, what will be the value of the following expression?**
**5 ÷ 5 + 5 – 10 × 10 = ?**

**Ans**

✗ 1. 10

✗ 2. 4

✗ 3. 15

✓ 4. 5

Question ID : **26433068611**
Status : **Answered**
Chosen Option : **4**

**Q.16 Select the set in which the numbers are related in the same way as are the numbers of the following sets.**
**(NOTE : Operations should be performed on the whole numbers, without breaking down the numbers into its constituent digits. E.g. 13 – Operations on 13 such as adding /deleting /multiplying etc. to 13 can be performed. Breaking down 13 into 1 and 3 and then performing mathematical operations on 1 and 3 is NOT allowed)**
**(11, 33, 17), (18, 44, 21)**

**Ans**
✗ 1. (7, 32, 9)
✗ 2. (12, 40, 18)
✗ 3. (15, 34, 19)
✓ 4. (16, 43, 22)

Question ID : **264330126247**
Status : **Marked For Review**
Chosen Option : **3**

**Q.17 Which of the following letter-clusters should replace # and % so that the pattern and relationship followed between the letter-cluster pair on the left side of :: is the same as that on the right side of ::?**
**# : DKR :: PCL: %**

**Ans**
✗ 1. # = BNP, % = NFJ
✗ 2. # = BNQ, % = NFM
✓ 3. # = FHT, % = NFJ
✗ 4. # = COQ, % = OGH

Question ID : **264330121405**
Status : **Not Answered**
Chosen Option : **--**

**Q.18**

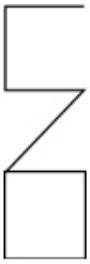

**Select the option in which the following figure is embedded. (Rotation is NOT allowed)**

**Ans**

✔ 1.

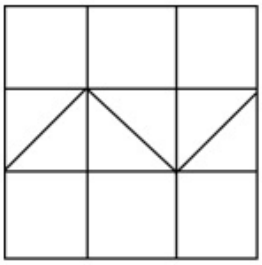

✘ 2.

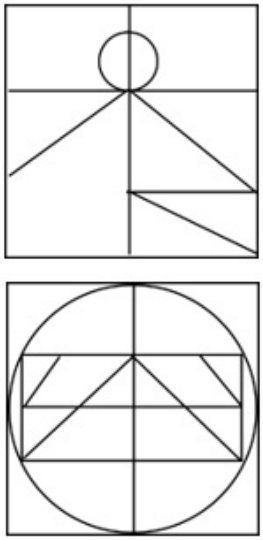

✘ 3.

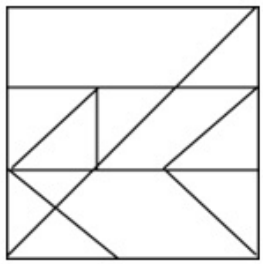

✘ 4.



Question ID : **264330121391**
Status : **Answered**
Chosen Option : **1**

**Q.19 In this question, a statement is followed by two courses of action, numbered I and II. You must assume everything in the statement to be true and on the basis of the information given in the statement, decide which course of action/s logically follows for pursuing.**
**Statement: A large number of the people of the city are diagnosed to be suffering from Malaria disease.**
**Course of Action:**
**I. The city municipal authorities should take immediate steps to carry out extensive fumigation in the city.**
**II. The people in the area should be advised to take steps to avoid mosquito bites.**

**Ans**
✔ 1. Both I and II follow
✘ 2. Only II follows
✘ 3. Only I follows
✘ 4. Neither I nor II follows

Question ID : **264330123207**
Status : **Answered**
Chosen Option : **1**

**Q.20 Select the correct combination of mathematical signs to sequentially replace the * signs and balance the given equation.**
**21 * 3 * 36 * 2 * 23 = 68**

**Ans**
✘ 1. ÷ × + −
✘ 2. ÷ − × +
✘ 3. + × − ÷
✔ 4. × − ÷ +

Question ID : **26433068105**
Status : **Answered**
Chosen Option : **4**

**Q.21**

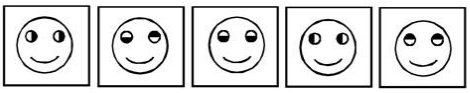

Out of the following five figures, four are alike in some manner and one differs from these in that manner. Select the odd figure.

**Ans**

✗ 1.

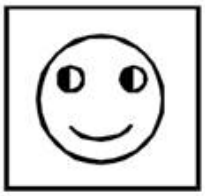

✗ 2.

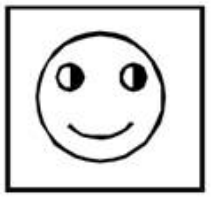

✗ 3.

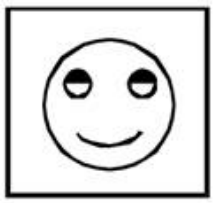

✓ 4.

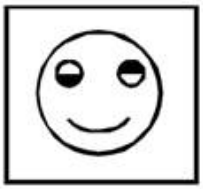

Question ID : **264330128889**
Status : **Answered**
Chosen Option : **4**

**Q.22 The second number in the given number-pairs is obtained by performing certain mathematical operation(s) on the first number. The same operation(s) is/are followed in all the number-pairs except one. Find that odd number-pair.**

**Ans**

✗ 1. 5 : 128

✓ 2. 7 : 352

✗ 3. 3 : 30

✗ 4. 1 : 4

Question ID : **264330126254**
Status : **Answered**
Chosen Option : **2**

**Q.23**

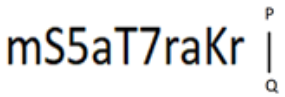

Select the correct mirror image of the given combination when the mirror is placed at 'PQ' as shown below.

**Ans**

✗ 1. 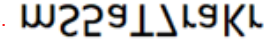

✗ 2. 

✓ 3. 

✗ 4. 

Question ID : **264330126296**
Status : **Answered**
Chosen Option : **3**

**Q.24** **'A # B' means 'A is the brother of B'.**
**'A @ B' means 'A is the daughter of B'.**
**'A & B' means 'A is the husband of B'.**
**'A % B' means 'A is the wife of B'.**
**If D @ N @ H & Y @ F % V, then how is N related to F?**

**Ans**

✓ 1. Daughter's daughter

✗ 2. Sister's daughter

✗ 3. Daughter

✗ 4. Son's wife

Question ID : **264330126287**
Status : **Answered**
Chosen Option : **1**

**Q.25** **A number has been denoted to each of the given letters. Select the option from the following four possible arrangements of these numbers that forms a meaningful word.**
**E = 1, Z = 2, L = 3, P = 4, U = 5, Z = 6**

**Ans**

✗ 1. 1,5,3,4,2,6

✓ 2. 4,5,6,2,3,1

✗ 3. 6,1,4,3,5,2

✗ 4. 4,5,1,6,2,3

Question ID : **264330121088**
Status : **Not Answered**
Chosen Option : **--**

**Q.26** **In the following question, the statement is followed by two conclusions. Which of the two conclusions is/are true?**
**Statement: M < K > I < J > H = G ≤ F**
**Conclusions: I. H= F**
**II. J > G**

**Ans**

✗ 1. Neither conclusion I nor II is true

✗ 2. Only conclusion I is true

✓ 3. Only conclusion II is true

✗ 4. Both conclusions I and II are true

Question ID : **26433057325**
Status : **Answered**
Chosen Option : **3**

**Q.27** **A question is given, followed by two statements numbered (I) and (II). You have to decide whether the data provided in the statements is sufficient to answer the question. Read both the statements and select the appropriate answer.**

**Question: Six people sit in two parallel rows. In Row 1 - J, K and L sit facing towards north, and in Row 2 - F, G and H sit facing towards south. Each person in a row faces a person in the other row. Who faces G?**

**Statements:**
**(I) H faces K; L faces an immediate neighbour of H.**
**(II) G sits at one of the extreme ends of the row; J sits to the immediate left of L.**

**Ans**
✔ 1. Data in statements I and II together is sufficient to answer the question
✘ 2. Data in statement II alone is sufficient to answer the question while data in statement I is not
✘ 3. Data in either statement I alone or statement II alone is sufficient to answer the question
✘ 4. Data in statement I alone is sufficient to answer the question while data in statement II is not

Question ID : **264330121195**
Status : **Answered**
Chosen Option : **1**

**Q.28** Directions: A statement is given followed by two inferences I and II. You have to consider the statement to be true even if it seems to be at variance with commonly known facts. You have to decide which of the given inferences, if any, follow from the given statement.

Statement:

National Expressway-A is the widest expressway and is used by few people. When people find an empty and wide road, people drive at high speed, which leads to accidents.

Inference:

I. All accidents happen due to over speeding.

II. High speed increases the risk of accident.

**Ans**
✘ 1. If neither I nor II follows
✔ 2. If only II follows
✘ 3. If only I follows
✘ 4. If both I and II follow

Question ID : **264330128900**
Status : **Answered**
Chosen Option : **2**

**Q.29** **In this question, two statements I and II have been given. These statements may be independent causes or effects of independent causes or a common cause. One of the statements maybe the effect of the other statement. Read both statements and select the correct answer.**
**I. This year College X reduced the cut-off marks to 50 from 60 for the entrance exam.**
**II. In the last two years, the Students Union in College X has been actively negotiating with the college administration regarding the Quality of food and Health and Hygiene standards at the College Canteen.**

**Ans**
✘ 1. II is the cause and I is its possible effect
✘ 2. I is the cause and II is its possible effect
✔ 3. Both I and II are effects of independent causes
✘ 4. Both I and II are independent causes

Question ID : **264330121453**
Status : **Answered**
Chosen Option : **3**

**Q.30**

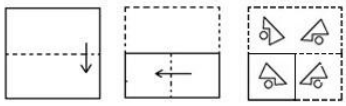

The sequence of folding a piece of paper and the manner in which the folded paper has been cut is shown below. Choose a figure which would most closely resemble the unfolded form of the paper.

**Ans**

✗ 1.

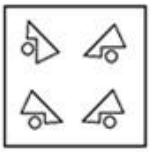

✗ 2.

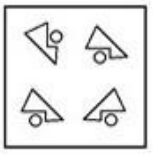

✓ 3.

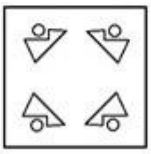

✗ 4.

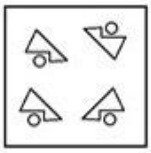

Question ID : **264330126303**
Status : **Answered**
Chosen Option : **3**

Section : **English Language and Comprehension**

**Q.1 Select the most appropriate option to fill in the blank.**

**The house they bought was_____spacious than their previous house.**

**Ans**
✗ 1. most
✓ 2. more
✗ 3. as
✗ 4. mostly

Question ID : **26433061505**
Status : **Answered**
Chosen Option : **2**

**Q.2 Select the option that can be used as a one-word substitute for the given group of words.**

**Willful destruction**

**Ans**
✗ 1. Disaster
✗ 2. Combustion
✗ 3. Calamity
✓ 4. Sabotage

Question ID : **26433072320**
Status : **Answered**
Chosen Option : **4**

**Q.3** **Sentences of a paragraph are given below in jumbled order. Arrange the sentences in the correct order to form a meaningful and coherent paragraph.**

**A. Tigers are the largest members of the cat family. They are found in many parts of Asia.**
**B. They mostly live in dark forests and sleep during the day. They come out for hunting pigs and deer by night.**
**C. It is assumed that, probably, around 3,000 tigers live in the wild. This species looks spectacular and grand and they are very graceful in their movements.**
**D. It is almost impossible for us to see them against a jungle background, especially when they are standing still, because of their striped coats. Unlike, most cats, the tiger likes bathing very much.**

**Ans**
✗ 1. CDBA
✗ 2. ABCD
✓ 3. ACBD
✗ 4. ADBC

Question ID : **26433070701**
Status : **Marked For Review**
Chosen Option : **2**

**Q.4** **Select the option that expresses the given sentence in reported speech.**
**Shikha said, "The heavy rain this week has spoiled all my travel plans."**

**Ans**
✓ 1. Shikha said that the heavy rain that week had spoiled all her travel plans.
✗ 2. Shikha told me that the heavy rain that week had spoiled all her travel plans.
✗ 3. Shikha said that the heavy rain this week had spoiled all her travel plans.
✗ 4. Shikha said that the heavy rain that week has spoiled all her travel plans.

Question ID : **26433059496**
Status : **Answered**
Chosen Option : **1**

**Q.5** **Replace the underlined word with its synonym to make the sentence more meaningful.**
**Narcotic drug addiction is in <u>vogue</u> these days, as it is the most popular form of substance abuse.**

**Ans**
✗ 1. standard
✗ 2. demand
✗ 3. obscurity
✓ 4. fashion

Question ID : **264330122757**
Status : **Marked For Review**
Chosen Option : **4**

**Q.6** **The following sentence has been split into four segments. Identify the segment that contains a grammatical error.**
**My father give up / smoking when / I was twelve / years old.**

**Ans**
✗ 1. I was twelve
✗ 2. smoking when
✓ 3. My father give up
✗ 4. years old

Question ID : **264330123923**
Status : **Answered**
Chosen Option : **3**

**Q.7 Select the INCORRECTLY spelt word.**

Ans
✗ 1. Decimate
✓ 2. Desedent
✗ 3. Descendant
✗ 4. Deceased

Question ID : **26433060474**
Status : **Marked For Review**
Chosen Option : **2**

**Q.8 Select the most appropriate meaning of the highlighted idiom.**
**The youth involved in the accident escaped by the skin of his teeth.**

Ans
✓ 1. Barely managed to escape
✗ 2. Very arrogant
✗ 3. Deficiency of funds
✗ 4. Always taking calculated decisions

Question ID : **264330120744**
Status : **Answered**
Chosen Option : **1**

**Q.9 Select the most appropriate ANTONYM of the underlined word.**

**The <u>colossal</u> building stood amidst the ruins bearing signs of Victorian architecture.**

Ans
✗ 1. Quaint
✓ 2. Tiny
✗ 3. Extraordinary
✗ 4. Enormous

Question ID : **26433070537**
Status : **Answered**
Chosen Option : **4**

**Q.10 The following sentence has been divided into parts. One of them may contain an error. Select the part that contains the error from the given options. If you don't find any error, mark 'No error' as your answer.**

**He lived close to / the train station, / yet travelled by bus.**

Ans
✗ 1. He lived close to
✗ 2. the train station
✓ 3. No error
✗ 4. yet travelled by bus

Question ID : **26433061471**
Status : **Not Answered**
Chosen Option : **--**

**Q.11** **Given below are four jumbled sentences. Select the option that gives their correct logical sequence.**
**A. They stand undefeated in the realms of Shakespeare and Homer.**
**B. India is a country where people are full of immense prolixity and exemplary storytelling.**
**C. Additionally, the philosophical discourse and discussions on various dilemmas of life associated with the Bhagavad Gita are highly appreciated by scholars from all over the world.**
**D. Mahabharata and Ramayana are two great examples of colossal works that unquestionably enjoy the virtue of being peak sources for the cultural ethos of the country.**

**Ans**
✔ 1. BDAC
✘ 2. DACB
✘ 3. BACD
✘ 4. ACBD

Question ID : **264330120997**
Status : **Marked For Review**
Chosen Option : **1**

**Q.12** **Sentences of a paragraph are given below in jumbled order. Arrange the sentences in the correct order to form a meaningful and coherent paragraph.**
**A. The principles that emerged from those trials, known as the Nuremberg Code, are broadly applicable to many types of health-related research involving human participants, including clinical trials.**
**B. The growing breadth and complexity of contemporary health challenges have produced a range of difficult questions that cannot always be adequately addressed by relying exclusively on existing policies, guidelines or codes of conduct.**
**C. Recent formal efforts to articulate international standards of ethics applicable to health and health care can be traced to the Nuremberg trials of 1947, during which the horrors of Nazi medical experiments came to light.**
**D. Ethical questions related to health, health care and public health cover topics as diverse as moral issues around reproduction, state obligations in the provision of health care services and appropriate measures to control infectious disease.**

**Ans**
✘ 1. ACDB
✘ 2. DABC
✔ 3. DCAB
✘ 4. DACB

Question ID : **26433060487**
Status : **Answered**
Chosen Option : **3**

**Q.13** **Select the option that can be used as a one-word substitute for the given group of words.**
**A person who admires himself or herself too much, especially their appearance**

**Ans**
✔ 1. Narcissist
✘ 2. Dictator
✘ 3. Egoist
✘ 4. Selfish

Question ID : **26433060822**
Status : **Answered**
Chosen Option : **1**

**Q.14 Select the option that expresses the given sentence in indirect speech.**

**My brother said to me, "Don't play in the rain."**

**Ans**
- ✗ 1. My brother assured me not to play in the rain.
- ✗ 2. My brother said to me don't play in the rain.
- ✓ 3. My brother forbade me to play in the rain.
- ✗ 4. My brother refused me to not play in the rain.

Question ID : **26433065167**
Status : **Marked For Review**
Chosen Option : **3**

**Q.15 Identify the INCORRECTLY spelt word in the given sentence.**
**One part of the philosophy of life's meaning consists of the systemetic attempt to identify what people have in mind when they think about the topic.**

**Ans**
- ✓ 1. systemetic
- ✗ 2. think
- ✗ 3. philosophy
- ✗ 4. attempt

Question ID : **26433061584**
Status : **Answered**
Chosen Option : **1**

**Q.16 Select the most appropriate ANTONYM of the underlined word.**

**The new Principal of the school is <u>stern</u>, yet he understands the needs of his subordinates.**

**Ans**
- ✗ 1. Desolate
- ✗ 2. Flippant
- ✗ 3. Noxious
- ✓ 4. Lenient

Question ID : **26433070532**
Status : **Answered**
Chosen Option : **4**

**Q.17 Select the option that expresses the given sentence in active voice.**
**The task has been completed.**

**Ans**
- ✗ 1. Someone will be completing the task.
- ✓ 2. Someone has completed the task.
- ✗ 3. Someone completes the task.
- ✗ 4. Someone has been completing the task.

Question ID : **264330123913**
Status : **Answered**
Chosen Option : **2**

**Q.18 Select the correct homonym from the given options to fill in the blank.**
**Which_____does the minister take to reach the Assembly?**

**Ans**
✗ 1. rot
✗ 2. riot
✓ 3. route
✗ 4. root

Question ID : **264330120788**
Status : **Answered**
Chosen Option : **3**

**Q.19 Select the most appropriate option to fill in the blank.**
**Vishal is going to read the story _____.**

**Ans**
✗ 1. load
✓ 2. aloud
✗ 3. allow
✗ 4. allowed

Question ID : **264330123032**
Status : **Answered**
Chosen Option : **2**

**Q.20 Select the most appropriate option that can substitute the underlined segment in the given sentence. If there is no need to substitute it, select 'No substitution required'.**

**Edward II is <u>tragic than</u> some other plays by the dramatist.**

**Ans**
✗ 1. the most tragic
✗ 2. No substitution required
✓ 3. less tragic than
✗ 4. as least tragic as

Question ID : **26433058620**
Status : **Answered**
Chosen Option : **3**

**Q.21 Select the option that expresses the given sentence in passive voice.**
**We can buy books online from Amazon.**

**Ans**
✓ 1. Books can be bought online from Amazon.
✗ 2. Books were to be bought online from Amazon.
✗ 3. Books are bought online from Amazon.
✗ 4. Books could be bought online from Amazon.

Question ID : **26433059195**
Status : **Answered**
Chosen Option : **1**

**Q.22 Select the option that expresses the given sentence in active voice.**
**My request should be considered.**

**Ans**
✓ 1. Please consider my request.
✗ 2. Please do consider mine request.
✗ 3. Please have consider my request.
✗ 4. Consider my request.

Question ID : **26433058534**
Status : **Answered**
Chosen Option : **1**

**Q.23 Select the appropriate idiom that can replace the underlined phrase in the following sentence.**

**My father's office is <u>at a close distance</u> from home.**

**Ans**
✗ 1. a part and parcel
✗ 2. at sixes and sevens
✓ 3. at a stone's throw
✗ 4. from hand to mouth

Question ID : **26433099085**
Status : **Answered**
Chosen Option : **3**

**Q.24 Select the most appropriate option to fill in the blank.**
**The friends decided to play cards to _____ time while waiting for the cab.**

**Ans**
✗ 1. move
✗ 2. ignore
✗ 3. ease
✓ 4. kill

Question ID : **26433058504**
Status : **Answered**
Chosen Option : **4**

**Q.25 Sentences of a paragraph are given below in jumbled order. Arrange the sentences in the correct order to form a meaningful and coherent paragraph.**

**A) Healthy, strong trees act as carbon sinks, offsetting carbon and reducing the effects of climate change.**
**B) Trees help to clean the air we breathe. Through their leaves and bark, they absorb harmful pollutants and release clean oxygen for us to breathe.**
**C) Increasing levels of carbon dioxide caused by deforestation and fossil fuel combustion trap heat in the atmosphere.**
**D) In urban environments, trees absorb pollutant gases like nitrogen oxides, ozone, and carbon monoxide, and sweep up particles like dust and smoke.**

**Ans**
✗ 1. DBAC
✓ 2. BDCA
✗ 3. ABCD
✗ 4. CDAB

Question ID : **26433065239**
Status : **Marked For Review**
Chosen Option : **2**

**Q.26 For the four-sentence (S1 to S4) paragraph below, sentences S1 and S4 are given. From the options P, Q, R and S select the appropriate sentences for S2 and S3, respectively.**

**(S1) The men and women took their places after the initial mingling, and immediately a surge of conversation filled the room.**
**(S2)**
**(S3)**
**(S4) One or two of the women were actually bouncing up and down on the sofa cushions.**

**(P) So, the two parties had to lean forward, their elbows on their knees.**
**(Q) At the beginning they mingled awkwardly, clutching their drinks, and walking here and there.**
**(R) Several people made a last-minute dash to the bathroom before the conversation could start.**
**(S) The men's chairs were far enough away from the women's couches.**

**Ans**
✗ 1. R, Q
✓ 2. S, P
✗ 3. P, R
✗ 4. Q, S

Question ID : **26433065209**
Status : **Answered**
Chosen Option : **1**

**Q.27 Select the option that expresses the given sentence in reported speech.**
**Raghav said to Meera, "Are you upset with me?"**

**Ans**
✓ 1. Raghav asked Meera if she was upset with him.
✗ 2. Raghav asked Meera if she was upset with me.
✗ 3. Raghav asked Meera if she was upset with her.
✗ 4. Raghav asked Meera why she was upset with him.

Question ID : **26433059501**
Status : **Answered**
Chosen Option : **1**

**Q.28 Select the most appropriate option to fill in the blank.**
**A good leader should be ready to _____ criticism.**

**Ans**
✓ 1. face
✗ 2. carry
✗ 3. settle
✗ 4. meet

Question ID : **26433058502**
Status : **Answered**
Chosen Option : **1**

**Q.29 Sentences of a paragraph are given below in jumbled order. Arrange the sentences in the correct order to form a meaningful and coherent paragraph.**

**a. Many fitness trainers encourage their clients to include these foods in their diet to build muscle.**
**b. Power foods can be included in your everyday diet in a variety of ways.**
**c. The secret to getting the most out of power foods is, of course, knowing how to cook them properly, buying seasonal produce and recognising your preferred flavour profile.**
**d. Power foods are high in nutrients such as fibre, potassium and minerals.**

**Ans**
✔ 1. d, a, b, c
✘ 2. b, c, a, d
✘ 3. a, d, b, c
✘ 4. d, b, c, a

Question ID : **264330123664**
Status : **Answered**
Chosen Option : **4**

**Comprehension:**

In the following passage, some words have been deleted. Read the passage carefully and select the most appropriate option to fill in each blank.
The Maasais live in (1)_____ very beautiful part of Africa. They live on the wide plains in southern and northern Kenya and northern Tanzania. The area (2)_____ of miles of rolling grass land, on which you can find thorny bushes and rocky hills. The people move from one place to another according to the seasons, looking for grasses and other plants (3)_____ which their cattle can graze. They have no permanent home. When they want to settle in a place for some time, they build a kind of camp called a 'Manyatta', where a few families live for a (4)_____ weeks or months. Then they move on again, taking their few belongings with them, and burning the old 'Manyatta' to the ground.

**SubQuestion No : 30**

**Q.30 Select the most appropriate option to fill in blank number 1.**

**Ans**
✔ 1. a
✘ 2. their
✘ 3. some
✘ 4. that

Question ID : **264330128950**
Status : **Marked For Review**
Chosen Option : **2**

**Comprehension:**

In the following passage, some words have been deleted. Read the passage carefully and select the most appropriate option to fill in each blank.
The Maasais live in (1)_____ very beautiful part of Africa. They live on the wide plains in southern and northern Kenya and northern Tanzania. The area (2)_____ of miles of rolling grass land, on which you can find thorny bushes and rocky hills. The people move from one place to another according to the seasons, looking for grasses and other plants (3)_____ which their cattle can graze. They have no permanent home. When they want to settle in a place for some time, they build a kind of camp called a 'Manyatta', where a few families live for a (4)_____ weeks or months. Then they move on again, taking their few belongings with them, and burning the old 'Manyatta' to the ground.

**SubQuestion No : 31**

**Q.31 Select the most appropriate option to fill in blank number 2.**

**Ans**
✘ 1. measures
✘ 2. considers
✘ 3. surrounds
✔ 4. consists

Question ID : **264330128951**
Status : **Answered**
Chosen Option : **4**

**Comprehension:**

In the following passage, some words have been deleted. Read the passage carefully and select the most appropriate option to fill in each blank.
The Maasais live in (1)_____ very beautiful part of Africa. They live on the wide plains in southern and northern Kenya and northern Tanzania. The area (2)_____ of miles of rolling grass land, on which you can find thorny bushes and rocky hills. The people move from one place to another according to the seasons, looking for grasses and other plants (3)_____ which their cattle can graze. They have no permanent home. When they want to settle in a place for some time, they build a kind of camp called a 'Manyatta', where a few families live for a (4)_____ weeks or months. Then they move on again, taking their few belongings with them, and burning the old 'Manyatta' to the ground.

**SubQuestion No : 32**

**Q.32 Select the most appropriate option to fill in blank number 3.**

**Ans**
✗ 1. by
✗ 2. at
✓ 3. on
✗ 4. with

Question ID : **264330128952**
Status : **Answered**
Chosen Option : **3**

**Comprehension:**

In the following passage, some words have been deleted. Read the passage carefully and select the most appropriate option to fill in each blank.
The Maasais live in (1)_____ very beautiful part of Africa. They live on the wide plains in southern and northern Kenya and northern Tanzania. The area (2)_____ of miles of rolling grass land, on which you can find thorny bushes and rocky hills. The people move from one place to another according to the seasons, looking for grasses and other plants (3)_____ which their cattle can graze. They have no permanent home. When they want to settle in a place for some time, they build a kind of camp called a 'Manyatta', where a few families live for a (4)_____ weeks or months. Then they move on again, taking their few belongings with them, and burning the old 'Manyatta' to the ground.

**SubQuestion No : 33**

**Q.33 Select the most appropriate option to fill in blank number 4.**

**Ans**
✗ 1. significant
✗ 2. least
✓ 3. few
✗ 4. little

Question ID : **264330128953**
Status : **Answered**
Chosen Option : **3**

**Comprehension:**

Read the given passage and answer the questions that follow.

We sit in the last row, bumped about but free of stares. The bus rolls out of the dull crossroads of the city, and we are soon in the open countryside, with fields of sunflowers as far as the eye can see, their heads all facing us. Where there is no water, the land reverts to the desert. While still on level ground, we see in the distance the tall range of the Mount Bogda, abrupt like a shining prism laid horizontally on the desert surface. It is over 5,000 metres high, and the peaks are under permanent snow, in powerful contrast to the flat desert all around. Heaven lake lies part of the way up this range, about 2,000 metres above sea level, at the foot of one of the highest snow-peaks.

As the bus climbs, the sky, brilliant before, grows overcast. I have brought nothing warm to wear. It is all down at the hotel in Urumqi. Rain begins to fall. The man behind me is eating overpoweringly smelly goat's cheese. The bus window leaks inhospitably but reveals a beautiful view. We have passed quickly from the desert through arable land to pasture and the ground is now green with grass, the slopes dark with pine. A few cattle drink at a clear stream flowing past moss-covered stones; it is a Constable landscape. The stream changes into a white torrent, and as we climb higher I wish more and more that I had brought with me something warmer than the pair of shorts that have served me so well in the desert. The stream (which, we are told, rises in Heaven Lake) disappears, and we continue our slow ascent. About noon, we arrive at Heaven Lake, and look for a place to stay at the foot, which is the resort area. We get a room in a small cottage, and I am happy to note that there are thick quilts on the bed.

Standing outside the cottage, we survey our surroundings. Heaven Lake is long, sardine-shaped and fed by snowmelt from a stream at its head. The lake is an intense blue, surrounded on all sides by green mountain walls, dotted with distant sheep. At the head of the lake, beyond the delta of the inflowing stream, is a massive snow-capped peak which dominates the vista; it is part of a series of peaks that culminate, a little out of view, in Mount Bogda itself.

For those who live in the resort, there is a small mess-hall by the shore. We eat here sometimes, and sometimes buy food from the vendors outside, who sell kabab and naan until the last buses leave. The kababs, cooked on skewers over charcoal braziers, are particularly good; highly spiced and well-done. Horse's milk is available too from the local Kazakh herdsmen, but I decline this. I am so affected by the cold that Mr. Cao, the relaxed young man who runs the mess, lends me a spare pair of trousers, several sizes too large but more than comfortable. Once I am warm again, I feel a pre-dinner spurt of energy—dinner will be long in coming—and I ask him whether the lake is good for swimming in.

**SubQuestion No : 34**

**Q.34 Select an appropriate title for the passage.**

**Ans**

✗ 1. Peasant Life

✗ 2. Journey to Mount Bogda

✓ 3. Lake Heaven

✗ 4. Shorts to Trousers

Question ID : **264330128932**
Status : **Answered**
Chosen Option : **2**

**Comprehension:**

Read the given passage and answer the questions that follow.

We sit in the last row, bumped about but free of stares. The bus rolls out of the dull crossroads of the city, and we are soon in the open countryside, with fields of sunflowers as far as the eye can see, their heads all facing us. Where there is no water, the land reverts to the desert. While still on level ground, we see in the distance the tall range of the Mount Bogda, abrupt like a shining prism laid horizontally on the desert surface. It is over 5,000 metres high, and the peaks are under permanent snow, in powerful contrast to the flat desert all around. Heaven lake lies part of the way up this range, about 2,000 metres above sea level, at the foot of one of the highest snow-peaks.

As the bus climbs, the sky, brilliant before, grows overcast. I have brought nothing warm to wear. It is all down at the hotel in Urumqi. Rain begins to fall. The man behind me is eating overpoweringly smelly goat's cheese. The bus window leaks inhospitably but reveals a beautiful view. We have passed quickly from the desert through arable land to pasture and the ground is now green with grass, the slopes dark with pine. A few cattle drink at a clear stream flowing past moss-covered stones; it is a Constable landscape. The stream changes into a white torrent, and as we climb higher I wish more and more that I had brought with me something warmer than the pair of shorts that have served me so well in the desert. The stream (which, we are told, rises in Heaven Lake) disappears, and we continue our slow ascent. About noon, we arrive at Heaven Lake, and look for a place to stay at the foot, which is the resort area. We get a room in a small cottage, and I am happy to note that there are thick quilts on the bed.

Standing outside the cottage, we survey our surroundings. Heaven Lake is long, sardine-shaped and fed by snowmelt from a stream at its head. The lake is an intense blue, surrounded on all sides by green mountain walls, dotted with distant sheep. At the head of the lake, beyond the delta of the inflowing stream, is a massive snow-capped peak which dominates the vista; it is part of a series of peaks that culminate, a little out of view, in Mount Bogda itself.

For those who live in the resort, there is a small mess-hall by the shore. We eat here sometimes, and sometimes buy food from the vendors outside, who sell kabab and naan until the last buses leave. The kababs, cooked on skewers over charcoal braziers, are particularly good; highly spiced and well-done. Horse's milk is available too from the local Kazakh herdsmen, but I decline this. I am so affected by the cold that Mr. Cao, the relaxed young man who runs the mess, lends me a spare pair of trousers, several sizes too large but more than comfortable. Once I am warm again, I feel a pre-dinner spurt of energy—dinner will be long in coming—and I ask him whether the lake is good for swimming in.

**SubQuestion No : 35**

**Q.35 What is the tone of the passage?**

**Ans**

✗ 1. Angry

✗ 2. Agitated

✗ 3. Romantic

✓ 4. Serene

Question ID : **264330128931**
Status : **Answered**
Chosen Option : **4**

**Comprehension:**

Read the given passage and answer the questions that follow.

We sit in the last row, bumped about but free of stares. The bus rolls out of the dull crossroads of the city, and we are soon in the open countryside, with fields of sunflowers as far as the eye can see, their heads all facing us. Where there is no water, the land reverts to the desert. While still on level ground, we see in the distance the tall range of the Mount Bogda, abrupt like a shining prism laid horizontally on the desert surface. It is over 5,000 metres high, and the peaks are under permanent snow, in powerful contrast to the flat desert all around. Heaven lake lies part of the way up this range, about 2,000 metres above sea level, at the foot of one of the highest snow-peaks.

As the bus climbs, the sky, brilliant before, grows overcast. I have brought nothing warm to wear. It is all down at the hotel in Urumqi. Rain begins to fall. The man behind me is eating overpoweringly smelly goat's cheese. The bus window leaks inhospitably but reveals a beautiful view. We have passed quickly from the desert through arable land to pasture and the ground is now green with grass, the slopes dark with pine. A few cattle drink at a clear stream flowing past moss-covered stones; it is a Constable landscape. The stream changes into a white torrent, and as we climb higher I wish more and more that I had brought with me something warmer than the pair of shorts that have served me so well in the desert. The stream (which, we are told, rises in Heaven Lake) disappears, and we continue our slow ascent. About noon, we arrive at Heaven Lake, and look for a place to stay at the foot, which is the resort area. We get a room in a small cottage, and I am happy to note that there are thick quilts on the bed.

Standing outside the cottage, we survey our surroundings. Heaven Lake is long, sardine-shaped and fed by snowmelt from a stream at its head. The lake is an intense blue, surrounded on all sides by green mountain walls, dotted with distant sheep. At the head of the lake, beyond the delta of the inflowing stream, is a massive snow-capped peak which dominates the vista; it is part of a series of peaks that culminate, a little out of view, in Mount Bogda itself.

For those who live in the resort, there is a small mess-hall by the shore. We eat here sometimes, and sometimes buy food from the vendors outside, who sell kabab and naan until the last buses leave. The kababs, cooked on skewers over charcoal braziers, are particularly good; highly spiced and well-done. Horse's milk is available too from the local Kazakh herdsmen, but I decline this. I am so affected by the cold that Mr. Cao, the relaxed young man who runs the mess, lends me a spare pair of trousers, several sizes too large but more than comfortable. Once I am warm again, I feel a pre-dinner spurt of energy—dinner will be long in coming—and I ask him whether the lake is good for swimming in.

**SubQuestion No : 36**

**Q.36 What is the protagonist wearing in the bus?**

**Ans**

✗ 1. Trousers

✓ 2. A pair of shorts

✗ 3. A dhoti

✗ 4. Long sleeved shirt

Question ID : **264330128930**
Status : **Marked For Review**
Chosen Option : **2**

**Comprehension:**

Read the given passage and answer the questions that follow.

We sit in the last row, bumped about but free of stares. The bus rolls out of the dull crossroads of the city, and we are soon in the open countryside, with fields of sunflowers as far as the eye can see, their heads all facing us. Where there is no water, the land reverts to the desert. While still on level ground, we see in the distance the tall range of the Mount Bogda, abrupt like a shining prism laid horizontally on the desert surface. It is over 5,000 metres high, and the peaks are under permanent snow, in powerful contrast to the flat desert all around. Heaven lake lies part of the way up this range, about 2,000 metres above sea level, at the foot of one of the highest snow-peaks.

As the bus climbs, the sky, brilliant before, grows overcast. I have brought nothing warm to wear. It is all down at the hotel in Urumqi. Rain begins to fall. The man behind me is eating overpoweringly smelly goat's cheese. The bus window leaks inhospitably but reveals a beautiful view. We have passed quickly from the desert through arable land to pasture and the ground is now green with grass, the slopes dark with pine. A few cattle drink at a clear stream flowing past moss-covered stones; it is a Constable landscape. The stream changes into a white torrent, and as we climb higher I wish more and more that I had brought with me something warmer than the pair of shorts that have served me so well in the desert. The stream (which, we are told, rises in Heaven Lake) disappears, and we continue our slow ascent. About noon, we arrive at Heaven Lake, and look for a place to stay at the foot, which is the resort area. We get a room in a small cottage, and I am happy to note that there are thick quilts on the bed.

Standing outside the cottage, we survey our surroundings. Heaven Lake is long, sardine-shaped and fed by snowmelt from a stream at its head. The lake is an intense blue, surrounded on all sides by green mountain walls, dotted with distant sheep. At the head of the lake, beyond the delta of the inflowing stream, is a massive snow-capped peak which dominates the vista; it is part of a series of peaks that culminate, a little out of view, in Mount Bogda itself.

For those who live in the resort, there is a small mess-hall by the shore. We eat here sometimes, and sometimes buy food from the vendors outside, who sell kabab and naan until the last buses leave. The kababs, cooked on skewers over charcoal braziers, are particularly good; highly spiced and well-done. Horse's milk is available too from the local Kazakh herdsmen, but I decline this. I am so affected by the cold that Mr. Cao, the relaxed young man who runs the mess, lends me a spare pair of trousers, several sizes too large but more than comfortable. Once I am warm again, I feel a pre-dinner spurt of energy—dinner will be long in coming—and I ask him whether the lake is good for swimming in.

**SubQuestion No : 37**

**Q.37 Select the most appropriate ANTONYM of the word 'accept' from the passage.**

**Ans**

✔ 1. Decline

✘ 2. Reject

✘ 3. Turn down

✘ 4. Refuse

Question ID : **264330128933**
Status : **Marked For Review**
Chosen Option : **2**

**Comprehension:**

Read the following passage and answer the questions given after it.
The number of Indian students going abroad for higher studies has increased by 68.79 per cent in the past year, according to data provided by the Minister of State in the Ministry of Education, Subhas Sarkar. As per the data provided by him in the Lok Sabha, the number of Indians enrolled in foreign varsities increased from 4.44 lakh in 2021 to 7.5 lakh in 2022.
He clarified that while the Bureau of Immigration and Ministry of Home Affairs maintain departure and arrival data of Indians, there is no index for capturing the category of Indians going abroad for higher education.
"Purpose of Indians going abroad for higher education is captured manually based either on their verbal disclosure or the type of visa of the destination country produced by them at the time of immigration clearance," Sarkar said.
According to the data provided by the ministry, the number of Indian nationals increased from 4.54 lakh in 2017 to 5.17 lakh in 2018. There was a significant increase in 2019 as well, with 5.86 lakh students flying out of the country. However, during the Covid pandemic, the number of Indian nationals in foreign varsities saw a drastic dip as only 2.59 lakh students were registered. While the number continued to remain low, it saw a slight increase in 2021 with 4.44 lakh registrations. However, the number has significantly jumped to 7.5 lakh in 2022. The increase in the number of Indian nationals abroad corresponds with the latest immigration reports from some of the popular study-abroad destinations such as the US, UK, and Australia. For the UK, the Immigration Statistics Report states that 127,731 visas were granted to Indian students in September 2022, an increase of 93,470 (+273 per cent) against 34,261 in 2019. Similarly, in the US, the number of Indian students has more than doubled, and the Open Doors Report 2022 has predicted that the number of Indian students heading to America is likely to surpass those from China in 2022-23.

**SubQuestion No : 38**

**Q.38 How do we know the number of students getting visas for studies in UK?**

**Ans**
✔ 1. from the Immigration Statistics Report
✘ 2. from the records of Ministry of Home Affairs
✘ 3. from the Ministry of Education
✘ 4. from the records of the Bureau of Immigration

Question ID : **264330128822**
Status : **Answered**
Chosen Option : **1**

**Comprehension:**

Read the following passage and answer the questions given after it.
The number of Indian students going abroad for higher studies has increased by 68.79 per cent in the past year, according to data provided by the Minister of State in the Ministry of Education, Subhas Sarkar. As per the data provided by him in the Lok Sabha, the number of Indians enrolled in foreign varsities increased from 4.44 lakh in 2021 to 7.5 lakh in 2022.
He clarified that while the Bureau of Immigration and Ministry of Home Affairs maintain departure and arrival data of Indians, there is no index for capturing the category of Indians going abroad for higher education.
"Purpose of Indians going abroad for higher education is captured manually based either on their verbal disclosure or the type of visa of the destination country produced by them at the time of immigration clearance," Sarkar said.
According to the data provided by the ministry, the number of Indian nationals increased from 4.54 lakh in 2017 to 5.17 lakh in 2018. There was a significant increase in 2019 as well, with 5.86 lakh students flying out of the country. However, during the Covid pandemic, the number of Indian nationals in foreign varsities saw a drastic dip as only 2.59 lakh students were registered. While the number continued to remain low, it saw a slight increase in 2021 with 4.44 lakh registrations. However, the number has significantly jumped to 7.5 lakh in 2022. The increase in the number of Indian nationals abroad corresponds with the latest immigration reports from some of the popular study-abroad destinations such as the US, UK, and Australia. For the UK, the Immigration Statistics Report states that 127,731 visas were granted to Indian students in September 2022, an increase of 93,470 (+273 per cent) against 34,261 in 2019. Similarly, in the US, the number of Indian students has more than doubled, and the Open Doors Report 2022 has predicted that the number of Indian students heading to America is likely to surpass those from China in 2022-23.

**SubQuestion No : 39**

**Q.39 In 2019, how many Indian students went abroad?**

**Ans**
✗ 1. 4.44 lakh
✗ 2. 5.17 lakh
✗ 3. 4.54 lakh
✓ 4. 5.86 lakh

Question ID : **264330128821**
Status : **Answered**
Chosen Option : **4**

**Comprehension:**

Read the following passage and answer the questions given after it.
The number of Indian students going abroad for higher studies has increased by 68.79 per cent in the past year, according to data provided by the Minister of State in the Ministry of Education, Subhas Sarkar. As per the data provided by him in the Lok Sabha, the number of Indians enrolled in foreign varsities increased from 4.44 lakh in 2021 to 7.5 lakh in 2022.
He clarified that while the Bureau of Immigration and Ministry of Home Affairs maintain departure and arrival data of Indians, there is no index for capturing the category of Indians going abroad for higher education.
"Purpose of Indians going abroad for higher education is captured manually based either on their verbal disclosure or the type of visa of the destination country produced by them at the time of immigration clearance," Sarkar said.
According to the data provided by the ministry, the number of Indian nationals increased from 4.54 lakh in 2017 to 5.17 lakh in 2018. There was a significant increase in 2019 as well, with 5.86 lakh students flying out of the country. However, during the Covid pandemic, the number of Indian nationals in foreign varsities saw a drastic dip as only 2.59 lakh students were registered. While the number continued to remain low, it saw a slight increase in 2021 with 4.44 lakh registrations. However, the number has significantly jumped to 7.5 lakh in 2022. The increase in the number of Indian nationals abroad corresponds with the latest immigration reports from some of the popular study-abroad destinations such as the US, UK, and Australia. For the UK, the Immigration Statistics Report states that 127,731 visas were granted to Indian students in September 2022, an increase of 93,470 (+273 per cent) against 34,261 in 2019. Similarly, in the US, the number of Indian students has more than doubled, and the Open Doors Report 2022 has predicted that the number of Indian students heading to America is likely to surpass those from China in 2022-23.

**SubQuestion No : 40**

**Q.40 Which of the following countries is not very popular with Indian students for studies?**

**Ans**
✗ 1. UK
✓ 2. China
✗ 3. USA
✗ 4. Australia

Question ID : **264330128823**
Status : **Answered**
Chosen Option : **2**

**Comprehension:**

Read the following passage and answer the questions given after it.
The number of Indian students going abroad for higher studies has increased by 68.79 per cent in the past year, according to data provided by the Minister of State in the Ministry of Education, Subhas Sarkar. As per the data provided by him in the Lok Sabha, the number of Indians enrolled in foreign varsities increased from 4.44 lakh in 2021 to 7.5 lakh in 2022.
He clarified that while the Bureau of Immigration and Ministry of Home Affairs maintain departure and arrival data of Indians, there is no index for capturing the category of Indians going abroad for higher education.
"Purpose of Indians going abroad for higher education is captured manually based either on their verbal disclosure or the type of visa of the destination country produced by them at the time of immigration clearance," Sarkar said.
According to the data provided by the ministry, the number of Indian nationals increased from 4.54 lakh in 2017 to 5.17 lakh in 2018. There was a significant increase in 2019 as well, with 5.86 lakh students flying out of the country. However, during the Covid pandemic, the number of Indian nationals in foreign varsities saw a drastic dip as only 2.59 lakh students were registered. While the number continued to remain low, it saw a slight increase in 2021 with 4.44 lakh registrations. However, the number has significantly jumped to 7.5 lakh in 2022. The increase in the number of Indian nationals abroad corresponds with the latest immigration reports from some of the popular study-abroad destinations such as the US, UK, and Australia. For the UK, the Immigration Statistics Report states that 127,731 visas were granted to Indian students in September 2022, an increase of 93,470 (+273 per cent) against 34,261 in 2019. Similarly, in the US, the number of Indian students has more than doubled, and the Open Doors Report 2022 has predicted that the number of Indian students heading to America is likely to surpass those from China in 2022-23.

**SubQuestion No : 41**

**Q.41 The passage is mainly about**

**Ans**
✔ 1. Indians going abroad for higher studies
✘ 2. Indians enrolled in foreign universities
✘ 3. immigration of Indians to UK, US, and Australia
✘ 4. Indians going to America for higher studies

Question ID : **264330128820**
Status : **Marked For Review**
Chosen Option : **3**

**Comprehension:**

Read the following passage and answer the questions given after it.
From January 28 to February 4, 2023, a Chinese-operated, large white high-altitude balloon was seen in North American airspace, including Alaska, western Canada, and the contiguous United States. The American and Canadian militaries asserted that the balloon was for surveillance, while the Chinese government maintained it was a civilian meteorological research airship that had been blown off course. Analysts said that the balloon's flight path and structural characteristics made it dissimilar from those which have typically been used for meteorological research. The U.S. Department of State said that the balloon was capable of locating electronic communication devices, including mobile phones and radios, and that American U-2 reconnaissance aircraft deployed to track the balloon in the air revealed that the balloon carried antennas and other equipment "clearly for intelligence surveillance and inconsistent with the equipment on board weather balloons." The State Department said that the spy balloon was part of a global Chinese military-directed surveillance effort in which Chinese spy balloons have flown over more than 40 nations in five continents.
On February 4, the U.S. Air Force shot down the balloon over U.S. territorial waters off the coast of South Carolina, on the order of U.S. President Joe Biden. Debris from the wreckage was recovered and sent to the FBI Laboratory in Quantico, Virginia, for analysis.
The incident increased U.S.-China tensions. The incident prompted U.S. Secretary of State Antony Blinken to delay a diplomatic visit to Beijing, which was set to be his first since 2018. It also further strained Canada–China relations, as Canada summoned the Chinese ambassador because of the violation of Canadian airspace. On February 3, the U.S. Department of Defense announced that a second Chinese balloon was passing over Latin America, which China also said belonged to it. On February 10, the Air Force shot down another aerial object over U.S. territory at the order of President Biden.

**SubQuestion No : 42**

**Q.42 How did US make sure that the Balloon flying over its territory was a 'spy' balloon?**

**Ans**
✔ 1. it's reconnaissance aircraft saw the antennas and equipment of the balloon
✘ 2. it got the samples of the balloon checked in a lab
✘ 3. the FBI lab confirmed that it was a spy balloon
✘ 4. the analysts studied its flight path and said so

Question ID : **264330128807**
Status : **Answered**
Chosen Option : **1**

**Comprehension:**

Read the following passage and answer the questions given after it.
From January 28 to February 4, 2023, a Chinese-operated, large white high-altitude balloon was seen in North American airspace, including Alaska, western Canada, and the contiguous United States. The American and Canadian militaries asserted that the balloon was for surveillance, while the Chinese government maintained it was a civilian meteorological research airship that had been blown off course. Analysts said that the balloon's flight path and structural characteristics made it dissimilar from those which have typically been used for meteorological research. The U.S. Department of State said that the balloon was capable of locating electronic communication devices, including mobile phones and radios, and that American U-2 reconnaissance aircraft deployed to track the balloon in the air revealed that the balloon carried antennas and other equipment "clearly for intelligence surveillance and inconsistent with the equipment on board weather balloons." The State Department said that the spy balloon was part of a global Chinese military-directed surveillance effort in which Chinese spy balloons have flown over more than 40 nations in five continents.
On February 4, the U.S. Air Force shot down the balloon over U.S. territorial waters off the coast of South Carolina, on the order of U.S. President Joe Biden. Debris from the wreckage was recovered and sent to the FBI Laboratory in Quantico, Virginia, for analysis.
The incident increased U.S.-China tensions. The incident prompted U.S. Secretary of State Antony Blinken to delay a diplomatic visit to Beijing, which was set to be his first since 2018. It also further strained Canada–China relations, as Canada summoned the Chinese ambassador because of the violation of Canadian airspace. On February 3, the U.S. Department of Defense announced that a second Chinese balloon was passing over Latin America, which China also said belonged to it. On February 10, the Air Force shot down another aerial object over U.S. territory at the order of President Biden.

**SubQuestion No : 43**

**Q.43 The word 'contiguous' means**

**Ans**
✗ 1. far off
✓ 2. adjoining
✗ 3. separated
✗ 4. spreading

Question ID : **264330128806**
Status : **Marked For Review**
Chosen Option : **2**

**Comprehension:**

Read the following passage and answer the questions given after it.
From January 28 to February 4, 2023, a Chinese-operated, large white high-altitude balloon was seen in North American airspace, including Alaska, western Canada, and the contiguous United States. The American and Canadian militaries asserted that the balloon was for surveillance, while the Chinese government maintained it was a civilian meteorological research airship that had been blown off course. Analysts said that the balloon's flight path and structural characteristics made it dissimilar from those which have typically been used for meteorological research. The U.S. Department of State said that the balloon was capable of locating electronic communication devices, including mobile phones and radios, and that American U-2 reconnaissance aircraft deployed to track the balloon in the air revealed that the balloon carried antennas and other equipment "clearly for intelligence surveillance and inconsistent with the equipment on board weather balloons." The State Department said that the spy balloon was part of a global Chinese military-directed surveillance effort in which Chinese spy balloons have flown over more than 40 nations in five continents.
On February 4, the U.S. Air Force shot down the balloon over U.S. territorial waters off the coast of South Carolina, on the order of U.S. President Joe Biden. Debris from the wreckage was recovered and sent to the FBI Laboratory in Quantico, Virginia, for analysis.
The incident increased U.S.-China tensions. The incident prompted U.S. Secretary of State Antony Blinken to delay a diplomatic visit to Beijing, which was set to be his first since 2018. It also further strained Canada–China relations, as Canada summoned the Chinese ambassador because of the violation of Canadian airspace. On February 3, the U.S. Department of Defense announced that a second Chinese balloon was passing over Latin America, which China also said belonged to it. On February 10, the Air Force shot down another aerial object over U.S. territory at the order of President Biden.

**SubQuestion No : 44**

**Q.44 The passage is mainly about**

**Ans**
✔ 1. a Chinese spy balloon flying over US and Canadian territories
✘ 2. the strained relations between US and China
✘ 3. China's global military-directed surveillance
✘ 4. Chinese balloons flying all over the world

Question ID : **264330128805**
Status : **Answered**
Chosen Option : **1**

**Comprehension:**

Read the following passage and answer the questions given after it.
From January 28 to February 4, 2023, a Chinese-operated, large white high-altitude balloon was seen in North American airspace, including Alaska, western Canada, and the contiguous United States. The American and Canadian militaries asserted that the balloon was for surveillance, while the Chinese government maintained it was a civilian meteorological research airship that had been blown off course. Analysts said that the balloon's flight path and structural characteristics made it dissimilar from those which have typically been used for meteorological research. The U.S. Department of State said that the balloon was capable of locating electronic communication devices, including mobile phones and radios, and that American U-2 reconnaissance aircraft deployed to track the balloon in the air revealed that the balloon carried antennas and other equipment "clearly for intelligence surveillance and inconsistent with the equipment on board weather balloons." The State Department said that the spy balloon was part of a global Chinese military-directed surveillance effort in which Chinese spy balloons have flown over more than 40 nations in five continents.
On February 4, the U.S. Air Force shot down the balloon over U.S. territorial waters off the coast of South Carolina, on the order of U.S. President Joe Biden. Debris from the wreckage was recovered and sent to the FBI Laboratory in Quantico, Virginia, for analysis.
The incident increased U.S.-China tensions. The incident prompted U.S. Secretary of State Antony Blinken to delay a diplomatic visit to Beijing, which was set to be his first since 2018. It also further strained Canada–China relations, as Canada summoned the Chinese ambassador because of the violation of Canadian airspace. On February 3, the U.S. Department of Defense announced that a second Chinese balloon was passing over Latin America, which China also said belonged to it. On February 10, the Air Force shot down another aerial object over U.S. territory at the order of President Biden.

**SubQuestion No : 45**

**Q.45 Read the statements given below.**
**A. The US Air Force shot down the Chinese balloon over US territorial waters.**
**B. Tensions between China and US have increased and the visit of the U.S. Secretary of State to Beijing has been postponed.**

**Ans**
✗ 1. A is false and B is true.
✗ 2. Both A and B are true but B is not the correct reason for A.
✗ 3. A is true and B is false.
✓ 4. Both A and B are true and B is the correct reason for A.

Question ID : **264330128808**
Status : **Answered**
Chosen Option : **4**

Section : **General Awareness**

**Q.1 What was India's rank in the Asia-Pacific Personalised Health Index released by the Economist Intelligence Unit in January 2021?**

**Ans**
✗ 1. 11th
✓ 2. 10th
✗ 3. 12th
✗ 4. 9th

Question ID : **26433072901**
Status : **Not Answered**
Chosen Option : **--**

**Q.2 Identify a type of season that is NOT a part of the four seasons of India.**

**Ans**
✓ 1. The southeast monsoon season
✗ 2. The hot weather season
✗ 3. The southwest monsoon season
✗ 4. The cold weather season

Question ID : **264330123844**
Status : **Not Answered**
Chosen Option : **--**

**Q.3 Who composed Tabaqat-i-Nasiri in the Delhi Sultanate period?**

Ans
✔ 1. Minhaj-us-Siraj
✘ 2. Ziauddin Barani
✘ 3. Hasan Nizami
✘ 4. Amir Khusrau

Question ID : **264330109013**
Status : **Not Answered**
Chosen Option : **--**

**Q.4 Which option correctly represents the countries in decreasing order of HDI, as released in September 2022?**

Ans
✘ 1. Denmark – Japan – Switzerland – Niger
✘ 2. Niger – Japan – Denmark – Switzerland
✔ 3. Switzerland – Denmark – Japan - Niger
✘ 4. Japan – Switzerland – Denmark - Niger

Question ID : **264330121483**
Status : **Marked For Review**
Chosen Option : **3**

**Q.5 Which part of the Constitution of India consists of the idea of a Welfare State?**

Ans
✘ 1. Preamble
✘ 2. Fundamental Duties
✔ 3. Directive Principles of State Policy
✘ 4. Fundamental Rights

Question ID : **264330110801**
Status : **Answered**
Chosen Option : **3**

**Q.6 Identify which of the following statements about agriculture in India are correct.**
**1. Rabi crops are sown in India from October to December and harvested from April to June.**
**2. Important crops grown during Rabi in India are paddy, maize, gram, soyabean and mustard.**
**3. Aus, Aman and Boro are three crops of paddy in Assam, West Bengal and Odisha.**

Ans
✔ 1. 1 and 3 only
✘ 2. 1, 2 and 3
✘ 3. 2 and 3 only
✘ 4. 1 and 2 only

Question ID : **264330121513**
Status : **Marked For Review**
Chosen Option : **4**

**Q.7 A light bulb working on a 18 V battery draws a current of 3 A. What will be the resistance of the bulb?**

Ans
✘ 1. 2 Ω
✔ 2. 6 Ω
✘ 3. 4 Ω
✘ 4. 3 Ω

Question ID : **264330109882**
Status : **Answered**
Chosen Option : **2**

**Q.8 Deficiency of which of the following vitamins causes excessive bleeding from wounds?**

Ans
✔ 1. Vitamin K
✘ 2. Vitamin D
✘ 3. Vitamin E
✘ 4. Vitamin A

Question ID : **26433064115**
Status : **Answered**
Chosen Option : **1**

**Q.9 Identify which of the following statements are correct.**
**1.Hindustan Copper Limited (HCL) was incorporated on 9 November 1967.**
**2.The Khetri Copper Complex (KCC) is located in Rajasthan.**
**3.The headquarters of Mineral Exploration Consultancy Ltd. is located in Jaipur.**

Ans
✔ 1. 1 and 2 only
✘ 2. 2 and 3 only
✘ 3. 1, 2 and 3
✘ 4. 1 and 3 only

Question ID : **264330121532**
Status : **Not Answered**
Chosen Option : **--**

**Q.10 In which year was the Estimates Committee constituted for the first time in India?**

Ans
✘ 1. 1949
✘ 2. 1948
✘ 3. 1947
✔ 4. 1950

Question ID : **26433064723**
Status : **Marked For Review**
Chosen Option : **2**

**Q.11 Which state recorded the lowest literacy rate in the 2011 census?**

Ans
✘ 1. Arunachal Pradesh
✘ 2. Maharashtra
✔ 3. Bihar
✘ 4. Kerala

Question ID : **264330109506**
Status : **Answered**
Chosen Option : **3**

**Q.12 In which year did Albert Einstein predict a new state of matter, the Bose-Einstein condensate (BEC), based on a quantum formulation by the Indian physicist Satyendra Nath Bose?**

Ans
✘ 1. 1935
✔ 2. 1924
✘ 3. 1919
✘ 4. 1930

Question ID : **264330123872**
Status : **Not Answered**
Chosen Option : **--**

**Q.13 In India, which of the following statements is true about the National Investment Fund?**
**Statements:**
**I. It was created in 2005.**
**II. 75% of its annual income was to be used for schemes promoting health, education and employment.**
**III. It was dissolved in 2018.**

**Ans**
✔ 1. Only statements I and II
✘ 2. Only statement I
✘ 3. Only statement II
✘ 4. Only statements I and III

Question ID : **26433059344**
Status : **Not Answered**
Chosen Option : **--**

**Q.14 Which of the following is considered a capital expense?**

**Ans**
✔ 1. Construction of school buildings
✘ 2. Pension
✘ 3. Payment of salaries
✘ 4. Subsidies

Question ID : **264330123883**
Status : **Answered**
Chosen Option : **1**

**Q.15 Which of the following statements are correct regarding the benefits of the retired President of India?**
**A. The former President of India will also be entitled to a monthly pension of ₹2.5 lakh.**
**B. He/She is entitled to a secretarial staff comprising a private secretary, a personal assistant, an additional private secretary, two peons, and office expenses up to ₹1 lakh per annum.**
**C. He/She is also entitled to free highest-class travel anywhere in India, accompanied by one person, by rail, air, or steamer.**

**Ans**
✔ 1. A, B and C
✘ 2. A and C only
✘ 3. B and C only
✘ 4. A and B only

Question ID : **264330121543**
Status : **Not Answered**
Chosen Option : **--**

**Q.16 Identify the correct statement.**

**Ans**
✘ 1. Specific resistance is dependent on the cross-sectional area of the wire.
✘ 2. Resistance of a wire depends on the length and density of the wire.
✘ 3. Specific resistance is the same for all conductors.
✔ 4. Resistance of a wire depends on the length and cross-section of the wire.

Question ID : **264330109879**
Status : **Answered**
Chosen Option : **1**

**Q.17 Which scientist suggested that the magnet must also exert an equal and opposite force on the current-carrying conductor?**

Ans
✗ 1. William Gilbert
✗ 2. Joseph Henry
✓ 3. Andre Marie Ampere
✗ 4. Michael Faraday

Question ID : **264330123853**
Status : **Not Answered**
Chosen Option : **--**

**Q.18 Which of the following is constituted under Article 280 of the Constitution of India?**

Ans
✗ 1. Central Vigilance Commission
✗ 2. National Commission for Women
✓ 3. Finance Commission
✗ 4. Advocate General

Question ID : **264330110588**
Status : **Answered**
Chosen Option : **3**

**Q.19**

Match List-I and List-II regarding the National Sports awards 2022.

| List-I | List-II |
|---|---|
| a) Arjun Award | i) Jiwanjot Singh Teja |
| b) Dronacharya Award Regular | ii) Seema Punia |
| c) Dronacharya Award Life time | iii) Ashwini Akkunji |
| d) Dhyanchand Award | iv) Dinesh Jawahar Lad |

Ans
✓ 1. a-ii, b-i, c-iv, d-iii
✗ 2. a-i, b-ii, c-iv, d-iii
✗ 3. a-i, b-ii, c-iii, d-iv
✗ 4. a-ii, b-i, c-iii, d-iv

Question ID : **264330122943**
Status : **Not Answered**
Chosen Option : **--**

**Q.20 Which of the following was the first B vitamin discovered in 1897?**

Ans
✗ 1. Biotin
✗ 2. Folate
✓ 3. Thiamine
✗ 4. Riboflavin

Question ID : **264330123820**
Status : **Marked For Review**
Chosen Option : **1**

**Q.21 What do you call the type of drugs that mimic the natural messenger by switching on the receptor?**

Ans
✗ 1. Depressants
✗ 2. Antagonists
✗ 3. Antidepressants
✓ 4. Agonist

Question ID : **264330123847**
Status : **Answered**
Chosen Option : **2**

**Q.22 Which of the following statements is/are correct regarding changes to Atal Pension Yojana Scheme (APY) done in 2022?**
**A. According to the new criteria, any citizen who is or has been an income-tax payer, shall not be eligible to join APY after 1 October 2022.**
**B. Subscribers would receive the guaranteed minimum monthly pension of ₹1,000 or ₹2,000 or ₹3,000 or ₹4,000 or ₹5,000 at the age of 80 years.**
**C. As per the new rules, subscribers can make contributions to APY on a monthly basis only.**

Ans
✗ 1. A and C only
✗ 2. A, B and C
✓ 3. A only
✗ 4. B and C only

Question ID : **264330122937**
Status : **Not Answered**
Chosen Option : **--**

**Q.23 The Act that is also known as 'Morley-Minto Reforms' is:**

Ans
✗ 1. Rowlatt Act, 1919
✗ 2. Government of India Act, 1912
✓ 3. Indian Councils Act, 1909
✗ 4. Government of India Act, 1935

Question ID : **26433055625**
Status : **Answered**
Chosen Option : **1**

**Q.24 Which of the following options is correct regarding sexually transmitted disease (STD)?**

**Statement A: Sexually transmitted diseases (STDs) are infections transmitted from an infected person to an uninfected person through sexual contact.**
**Statement B: HIV, HPV and Hepatitis B virus is responsible for STD.**

Ans
✗ 1. Both Statements A and B incorrect
✗ 2. Only Statement A is correct
✗ 3. Only Statement B is correct
✓ 4. Both Statements A and B correct

Question ID : **264330121164**
Status : **Answered**
Chosen Option : **4**

**Q.25 Bhimbetka, a noted site of the Palaeolithic period, is located in which state of India?**

**Ans**
✔ 1. Madhya Pradesh
✘ 2. Uttar Pradesh
✘ 3. Rajasthan
✘ 4. Bihar

Question ID : **264330108990**
Status : **Answered**
Chosen Option : **1**

Section : **Computer Knowledge Module**

**Q.1** Shading option in MS-Word 365 is used for _____.

**Ans**
✘ 1. changing the color of the selected text
✘ 2. making the text pop by highlighting it
✔ 3. changing the color behind the selected text
✘ 4. changing the color around the selected text

Question ID : **264330128775**
Status : **Marked For Review**
Chosen Option : **3**

**Q.2** Which among the following statements is incorrect?

**Ans**
✘ 1.
Some Trojans create backdoors to give malicious users access to the system.
✘ 2. Trojan looks like a legitimate software.
✘ 3.
Trojan spreads through user interaction such as opening an email attachment or downloading and executing a file from the Internet.
✔ 4. Trojan self-replicate and infects other files.

Question ID : **264330128774**
Status : **Answered**
Chosen Option : **1**

**Q.3** Which among the following is incorrect about Laser Printers?

**Ans**
✘ 1. Supports multiple fonts and sizes
✔ 2. Can print multiple copies at a time
✘ 3.
Uses laser lights for producing dots to form characters on a page
✘ 4. Fast speed

Question ID : **264330128784**
Status : **Marked For Review**
Chosen Option : **1**

**Q.4** Which of the following is keyboard shortcut to reload the current page in Google search engine?

**Ans**
✔ 1. F5
✘ 2. F7
✘ 3. F3
✘ 4. F1

Question ID : **264330128778**
Status : **Marked For Review**
Chosen Option : **2**

**Q.5** In MS-Excel 365 which of the following appears across the top of the screen and below the title bar and contains all the commands, formulas and features needed to create data-intense spreadsheets?

**Ans**
✘ 1. Status bar
✘ 2. Scroll bars
✘ 3. Ruler
✔ 4. Ribbon

Question ID : **264330128749**
Status : **Not Answered**
Chosen Option : **--**

**Q.6** Which among the following statements is incorrect?

**Ans**
✘ 1. The size of cache is usually small.
✔ 2. Cache memory stores data in permanent use.
✘ 3. Cache memory is faster than main memory.
✘ 4. Cache memory keeps the programs that can be run in a short amount of time.

Question ID : **264330128761**
Status : **Answered**
Chosen Option : **2**

**Q.7** _____ is a passage to connect two networks that may work on different networking models.

**Ans**
✘ 1. Router
✘ 2. Switch
✘ 3. Hub
✔ 4. Gateway

Question ID : **264330128767**
Status : **Answered**
Chosen Option : **3**

**Q.8** Which of the following is NOT an example of e-mail service provider?

I. Outlook

II. Gmail

III. Yandex

**Ans**
✗ 1. Only III
✓ 2. All are e-mail service providers
✗ 3. I and III
✗ 4. Only I

Question ID : **264330128756**
Status : **Answered**
Chosen Option : **1**

**Q.9** _____ cookies track you and expose your privacy.

**Ans**
✗ 1. Session
✓ 2. Third-party
✗ 3. Persistent
✗ 4. Zombi

Question ID : **264330128757**
Status : **Marked For Review**
Chosen Option : **4**

**Q.10** While _____, data transfers from the customers' machine to the server.

**Ans**
✗ 1. downloading
✗ 2. browsing
✓ 3. uploading
✗ 4. forwarding

Question ID : **264330128752**
Status : **Answered**
Chosen Option : **3**

**Q.11** The instruction that is not to be executed immediately is placed in the _____.

**Ans**
✗ 1. Memory Address Register (MAR)
✓ 2. Instruction Buffer Register (IBR)
✗ 3. Current Instruction Register (CIR)
✗ 4. Program Counter (PC)

Question ID : **264330128779**
Status : **Answered**
Chosen Option : **2**

**Q.12** Which among the following keyboard shortcuts is used to insert a hyperlink for the selected text in Microsoft Word?

**Ans**
✗ 1. Ctrl + M
✗ 2. Ctrl + Z
✓ 3. Ctrl + K
✗ 4. Ctrl + H

Question ID : **264330128763**
Status : **Not Answered**
Chosen Option : **--**

**Q.13** Which of the following option of print settings is used to choose only specific pages in MS-Word 365?

**Ans**
✗ 1. Print Current Page
✗ 2. Print Selection
✗ 3. Print All Pages
✓ 4. Custom Print

Question ID : **264330128773**
Status : **Answered**
Chosen Option : **2**

**Q.14** Video Graphics Array connectors are those which connect the monitor to a computer's video card and has _____ holes.

**Ans**
✗ 1. 18
✗ 2. 10
✗ 3. 12
✓ 4. 15

Question ID : **264330128766**
Status : **Not Answered**
Chosen Option : **--**

**Q.15** _____ is also known as electronic disk.

**Ans**
✗ 1. Network Storage Servers
✗ 2. USB Hard Drives
✓ 3. Solid-State Drive
✗ 4. USB Sticks

Question ID : **264330128762**
Status : **Answered**
Chosen Option : **2**

**Q.16** The memory unit that communicates directly with the CPU is called _____ memory.

**Ans**
✗ 1. cache
✗ 2. auxiliary
✗ 3. backup
✓ 4. main

Question ID : **264330128765**
Status : **Answered**
Chosen Option : **2**

**Q.17** Which of the following is correct option in MS-Excel 365, if a value in a cell of column A and row 10 is to be referred in a function or formula?

**Ans**
✗ 1. A10
✓ 2. A :10
✗ 3. A -10
✗ 4. 10A

Question ID : **264330128751**
Status : **Not Answered**
Chosen Option : **--**

**Q.18** _____ is a high-speed device used in CPU that is utilised to store data temporarily during processing.

**Ans**
✓ 1. Registers
✗ 2. Arithmetic and Logic Unit (ALU)
✗ 3. Control Unit
✗ 4. Auxiliary Memory

Question ID : **264330128760**
Status : **Answered**
Chosen Option : **4**

**Q.19** _____ is a type of malware that is often disguised as legitimate software.

**Ans**
✗ 1. Ransomware
✓ 2. Trojan
✗ 3. Roolkit
✗ 4. Keylogger

Question ID : **264330128728**
Status : **Marked For Review**
Chosen Option : **2**

**Q.20** _____ displays a list of utility configure the computer system and install software and hardware.

**Ans**
✗ 1. Run
✗ 2. Taskbar
✗ 3. Help and Support
✓ 4. Control Panel

Question ID : **264330128750**
Status : **Answered**
Chosen Option : **2**