Name _____ Period _____

Colored Images

Your Tasks

- ☐ Get introduced to how computers store colors
- ☐ Get Acquainted with the pixelation widget
- ☐ Explore more shades of color
- ☐ Create all the 3-bit color combinations
- ☐ Apply sampling to create an image with more shades of color
- ☐ Complete the reflection
- ☐ Receive credit for this lab guide

☐ Get introduced to how computers store colors

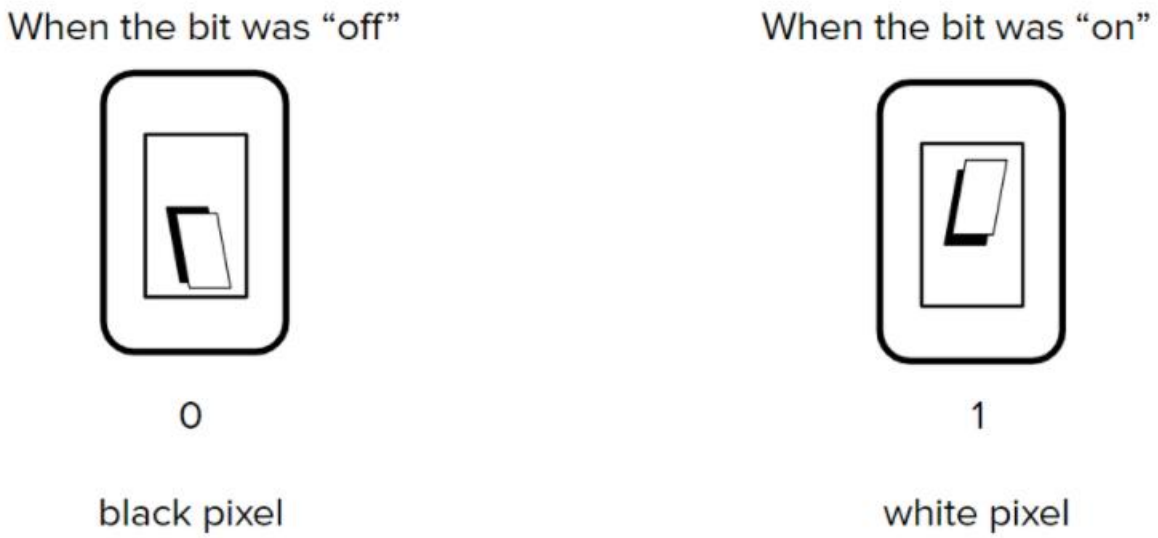

In the last lesson, we used 1 bit for each pixel. That meant we had only two choices for each pixel, black and white.

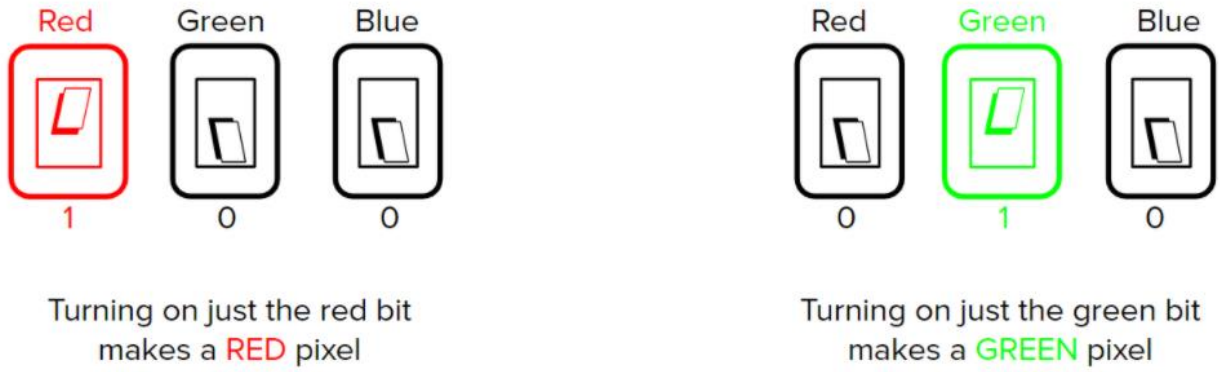

Today we will use 3 bits for each pixel. Each bit will control a different color of light: Red, Green, and Blue

How many different colors can be stored with 3 bits?

8

☐ Get acquainted with the color pixelation widget

In the lab we will be using the color pixelation widget. If you haven't already done so,

- Navigate to http://studio.code.org to create an account
- Join this course. You will need to get the course code from Ms. Pluska

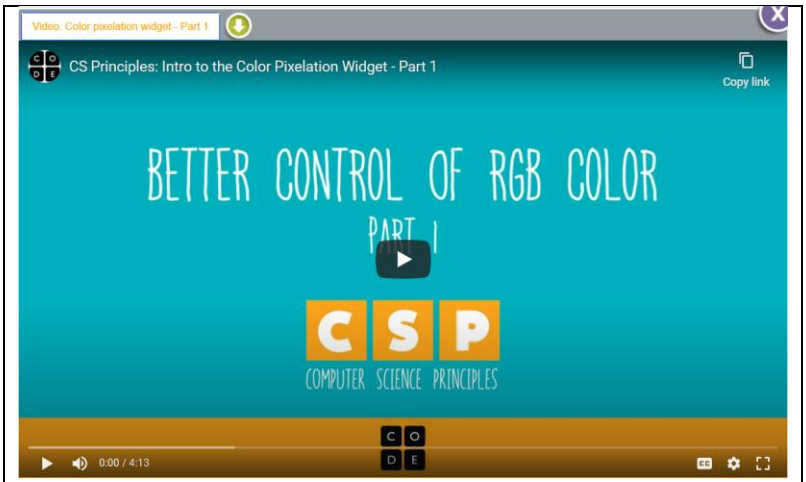

To learn more about the color pixelation widget watch the video below,

https://youtu.be/763E3_Z6Hng

To get started with the pixelation widget Navigate to https://studio.code.org/s/csp1-2021/lessons/8/levels/2

Just like before, use the sliders to adjust image width, height, and bits per pixel. The Bits per pixel is the number of bits required to represent our colors. Set this value to 3.	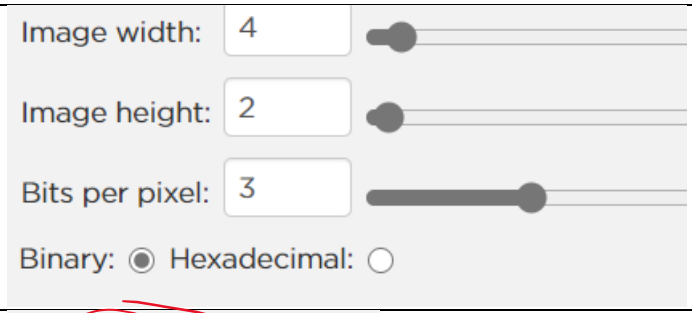
The first row of binary numbers in the console represent the width of the image. The second row represents the height. The third row represents the number of bits per pixel. Below the first three rows you can begin encoding the colors for each square.	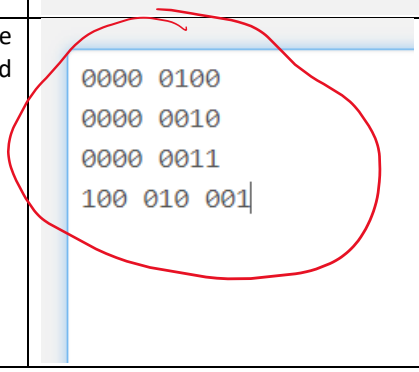

With three bits we can create 2^3 or 8 different colors. Figure out what these colors are and complete the grid.	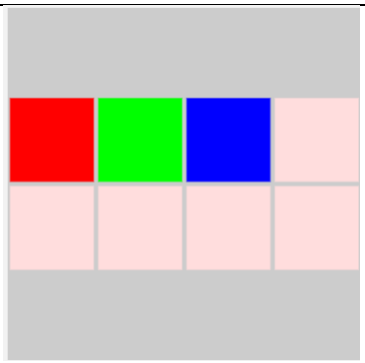

☐ Explore more shades of color

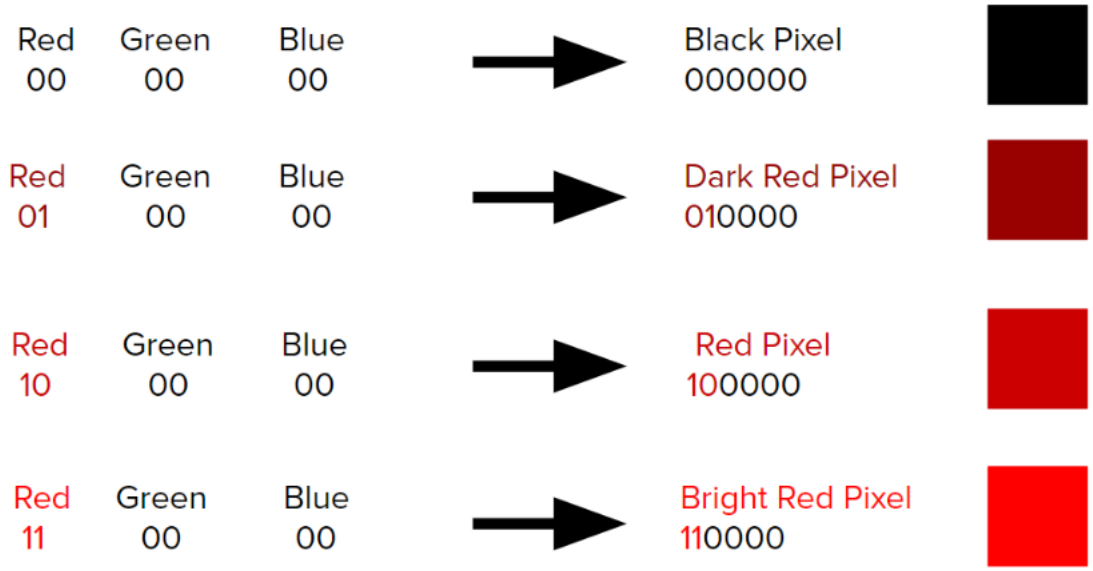

In this portion, you will use 2 bits to control each color of light. This will be 6 bits total for each pixel.

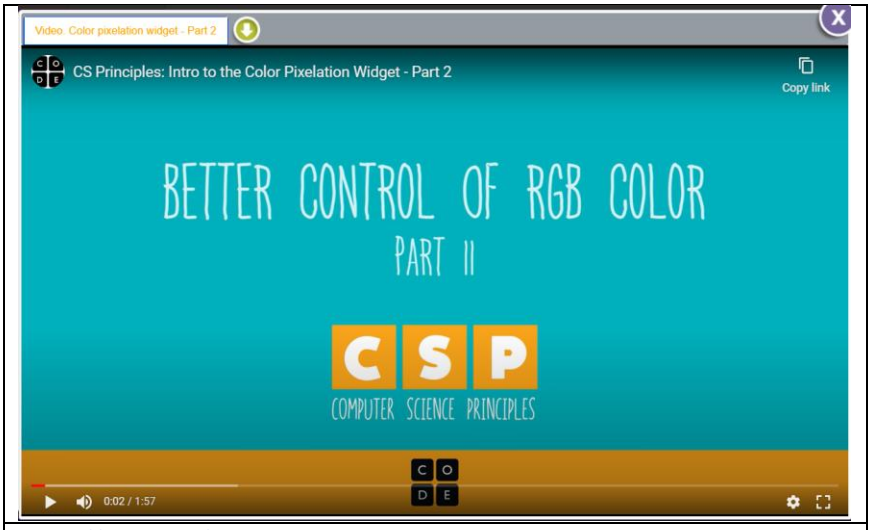

Navigate to https://studio.code.org/s/csp1-2021/lessons/8/levels/4 and watch the video to learn how to create more colors

https://youtu.be/xK9z51Tin4E

Now you will use 6 bits to represent each color. The first 2 represent red, the next 2 green, the last 2 blue.	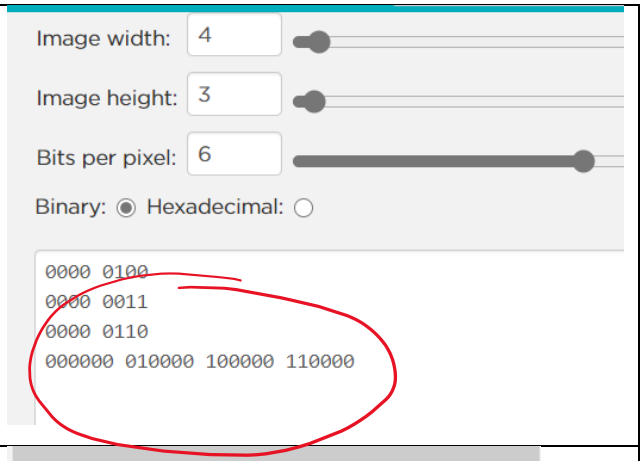
All the possible shades of red have been completed for you. Create all the possible shades of green and blue.	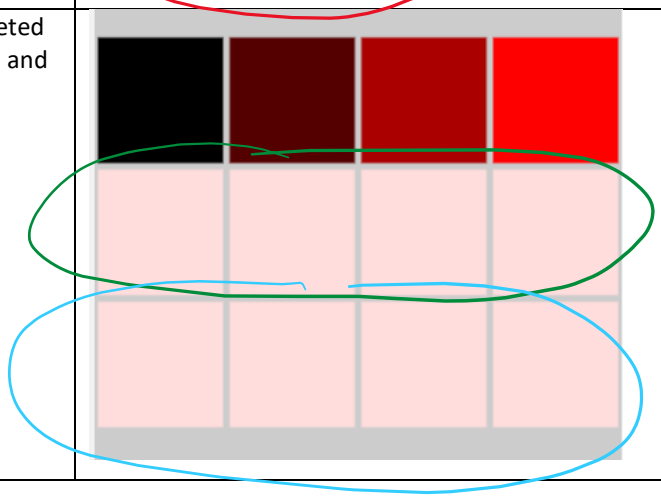

☐ Create all the three-bit color combinations

Navigate to the next stage

Now you will use 9 bits to represent each color. The first 3 represent red, the next 3 green, the last 3 blue.	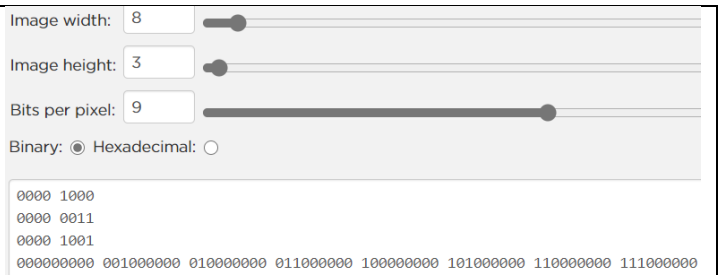
All the possible shades of red have been completed for you. Create all the possible shades of green and blue.	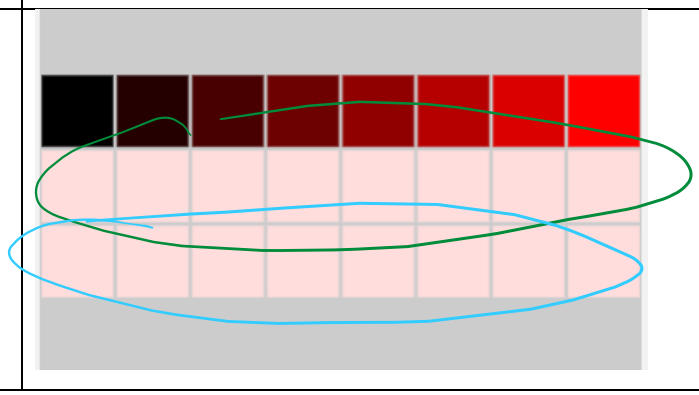

☐ Apply sampling to create an image with more shades of color

Navigate to the next stage

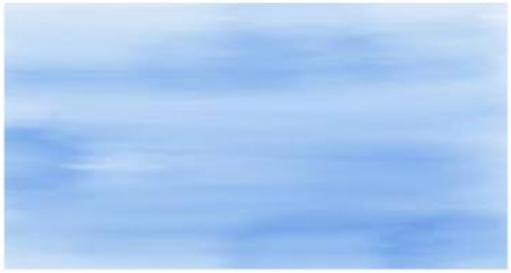

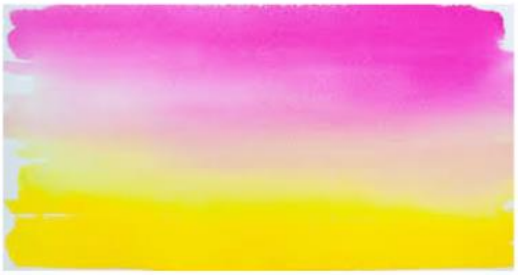

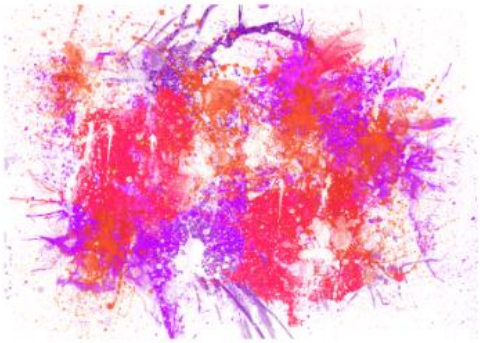

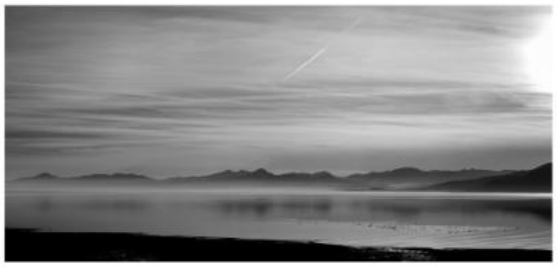

Pick a selection from one of the images below.

Navigate to the next stage (stage 8). Use sampling to match the color pattern as best you can using the widget. Don't worry if it doesn't match exactly! Remember, you can adjust the settings of the widget using the sliders, so you can experiment with using even more bits per pixel!

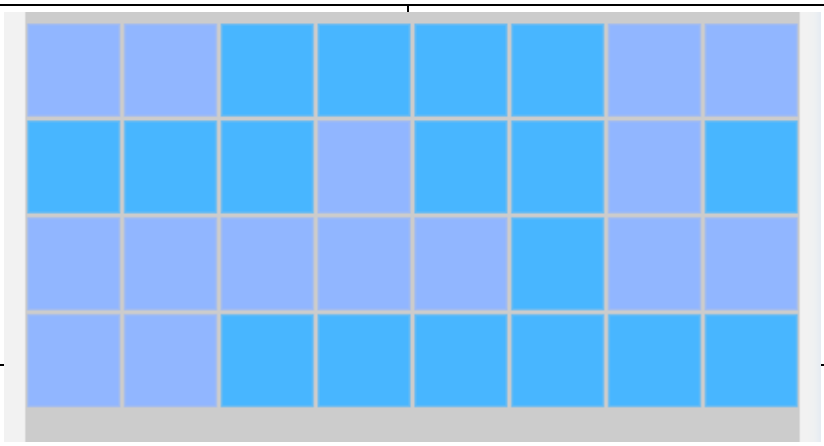

Compare the quality of your image with your partner. Click the "save image" button, then copy and paste your image into one of the boxes below. Have you partner do the same.

☐ Complete the reflection

1. Which statement about analog and digital images is true?

- ○ With advances in technology, digital images look exactly like the analog images they represent
- ○ Sampling an analog image more frequently produces a digital image with a better representation
- ○ Analog images come from data that is measured at regular intervals
- ○ Digital images come from data that is measured continuously

2. Describe how the process of sampling, RGB pixels, and binary sequences work together to display a digital color image.

They all work together to create a color image, sampling helps to decide how many bits are going to be needed for an image, RGB pixels assign which binary numbers are associated with a color and binary sequences show what to present on each pixel.

3. Computers actually use 24 bits to represent each color. How many shades of each color are there. How many different colors total can be created with 24 bits?

16777216 colors

☐ Complete the Receive credit for this lab guide

Submit this portion of the lab to Pluska to receive credit for the lab guide.