TEST NUMBER	QUESTION	IMAGE	POSSIBLE ANSWERS	CORRECT ANSWER
1	Which car has the right of way?	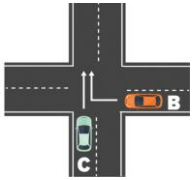	Car C **Car B** Car A	 Y
	Which car gives right of way?	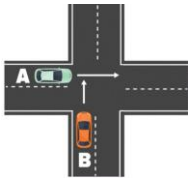	Car C Car B **Car A**	 Y
	Which car should stop? (A traffic circle)	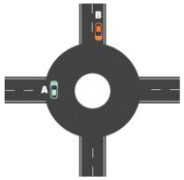	Car A Car C **Car B**	 Y
	Which car gives right of way?	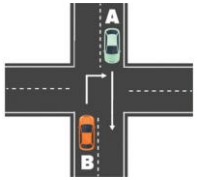	**Car B** Car C Car A	Y
	Which car gives right of way?	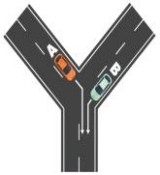	Car A **Car B** Car C	 Y
	Which car is breaking the law assuming both are moving?	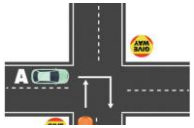	**Car B** Car A	Y

	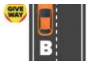	Car C	
The sign indicates:	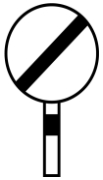	Hospital ahead. **End of speed restriction** Broken down vehicle ahead	Y
When approaching this sign, I should:	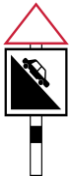	Disengage gears. **Engage a lower gear** Apply hand brake	Y
The sign indicates I am:	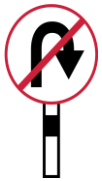	Permitted to make a 'U' turn **Prohibited from making a 'U' turn** Prohibited from turning right	Y
This sign indicates:	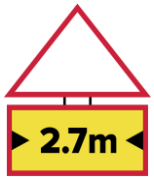	**Width restriction** Height restriction Cattle ahead	Y
At this sign I should:	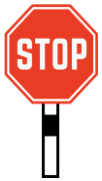	**Stop, and only proceed when the road is clear on both sides** Stop, and only proceed when the road is clear on the right Stop, and only proceed when the road is clear on the left	Y
This sign indicates that I:	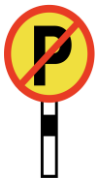	**May not park my vehicle** May park my vehicle Expect 'Lay-by' ahead	Y

A heavy vehicle may tow not more than:		One trailer **Three trailers** Two trailers	 **Y**
When carrying a passenger on my motorcycle, I must:		Have headlamps fitted Have the petrol tank filled **Have a pillion and foot rests firmly fixed**	 **Y**
If involved in a SERIOUS accident, I must:		Report to a hospital Report to police within 48 hours **Report to police as soon as possible, or within 24 hours.**	 **Y**
When traveling behind another vehicle at night, I must:		**Dip my headlamps** Switch on my sidelights Drive slowly	**Y**
When should a horn be used?		To attract a friend's attention **When warning another road user.** When cattle are blocking the road ahead	 **Y**
I may park no closer to a corner than:		9.5 meters 15 meters **7.5 meters**	 **Y**
At an intersection with a flashing amber robot, I would:		Wait until the road ahead is clear	

		Give right of way to vehicles from the left **Give right of way to vehicles from the right**	**Y**
In which circumstances would I proceed against a red robot?		**When the green arrow is illuminated** When there is no approaching traffic When the road is clear on the right	**Y**
Which is the correct robot light sequence?		Red, Amber, Green **Red, Green, Amber** Green, Red, Amber	**Y**
A driver sees a continuous white line in the centre of the road, he or she		May cross if there is no oncoming traffic **May not cross** May cross in rural areas	**Y**
A broken white line beside a continuous white line in the centre of the road indicates that:		I may overtake if the continuous white line is on my side **I may overtake if the broken line is on my side** I must keep well left	**Y**
A broken yellow line on the left hand side of the road indicates:		It may not be straddled **It may be straddled to overtake traffic which is turning right** It may be straddled to overtake cyclists	**Y**
What must you do when meeting a motor vehicle displaying 'L' plates?		Hoot if the vehicle is blocking your path **Exercise extreme caution**	**Y**

			Flash my headlights	
2	Which car goes last?	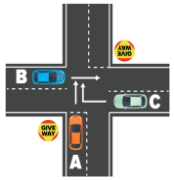	Car C **Car A** Car B	**Y**
	Which car is breaking the law assuming vehicles are moving?	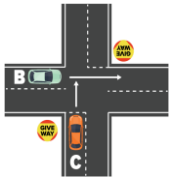	Car A **Car C** Car B	**Y**
	This sign indicates?	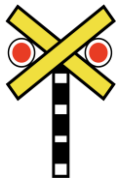	Railway station **Rail-road level crossing** An intersection	**Y**
	The driver may not park closer to the corner than:		6.5m 7m **All of the above**	**Y**
	Cyclists should ride:		As many as possible abreast Two abreast **Single file.**	**Y**
	When facing a red robot with an illuminated straight ahead Green arrow, I may:		**Proceed straight ahead** Turn right should I wish Not proceed	**Y**

Which is the correct light sequence at a robot?		**Amber, Red, Green** Red, Amber, Green Green, Red, Amber	**Y**
A continuous white line in the center of the road may:		Be crossed if the road ahead is clear **Not be crossed for the purposes of overtaking** Be crossed only on highways	**Y**
Direction arrows used in conjunction with prohibition lines on a road surface:		Are for information purposes only Relate to taxi drivers only **Have a regulatory effect**	**Y**
Which cars can move without breaking the law?	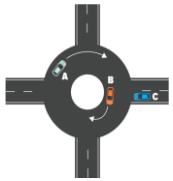	Car A and Car C Car B only **Both Car A and B**	**Y**
I should always yield right of way to		Ambulance and fire engine sounding a siren Presidential motorcade **All of the above**	**Y**
This sign indicates?	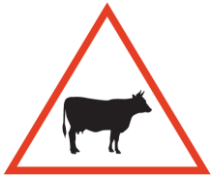	Danger of stray animals Danger of wild animals **Danger of farm animals**	**Y**
A solid yellow line on the left hand side of the road indicates:		It may be straddled to overtake traffic which is turning right	

		It may be straddled to overtake cyclists **It may not be straddled**	 **Y**
This sign indicates?		Hump ahead **Dip or ridge ahead** Mountains ahead	 **Y**
This sign means that:		Rail road level crossing ahead Traffic lights and rail road crossing ahead **Traffic lights out of order**	 **Y**
Which car stops?		**Car A** Car B Car C	**Y**
Which car moves last at this intersection?		Car B **Car A** Car C	 **Y**
Which car goes last?		Car C **Car B** Car A	 **Y**
When traveling at 90km/h I must leave a gap of:		**Six vehicle lengths** Five vehicle lengths	**Y**

		Seven vehicle lengths	
When approaching a give way sign:		I am obliged to stop before proceeding I am obliged to give way to traffic approaching the intersection on my right only **I may proceed with caution and without stopping provided there is no other**	**Y**
I must dip my headlamps:		When approaching a railway level crossing. **When driving in a well lit area** When approaching an urban area	**Y**
In rural areas where traffic is not controlled, I should give precedence to:		Traffic approaching from a road on the left. Traffic approaching from a road on the right. **Traffic already in the intersection regardless of which side it is coming from**	**Y**
The insignia of a warning sign is:		**A triangle** A circle A rectangle	**Y**
When approaching a narrow bridge, I must pay attention to:		Height restriction Length restriction **Width restriction**	**Y**
At a robot-controlled intersection where you have stopped over the pedestrian crossing lines, what do		Decide to carry on Reverse the vehicle	

			Stay where you are	**Y**
3	Before driving a motor vehicle on a public road, it must have the following:		Certificate of fitness and a repair card. Learner's licence. **Registration book, insurance and a vehicle licence.**	 **Y**
	The correct sequence of a robot traffic light is:		Amber, Green, Red. **Green, Amber, Red.** Red, Amber, Green	 **Y**
	When approaching a pedestrian crossing you should:		Sound the horn. Accelerate quickly over it. **Slow down and prepare to stop.**	 **Y**
	For cyclists not to interfere with other road users they should ride:		Two to three abreast. **Single file.** Completely off the road.	 **Y**
	A heavy vehicle towing independent trailers must have:		**Safety chains fitted to the trailers.** More pulling power. As many spare wheels as possible.	**Y**
	When approaching a slow moving combine harvester going in my direction of travel		I increase speed and overtake it I slow down and give it space to pass **I slow down and keep behind until its safe to overtake**	 **Y**

To drive a heavy vehicle you must have reached the age of:		Nineteen years. **Eighteen years.** Seventeen years.	 **Y**
Which car moves second at this intersection?	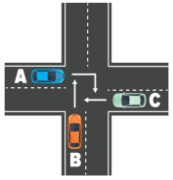	**Car A** Car B Car C	**Y**
Which car moves first at this intersection?	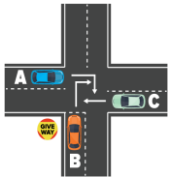	Car A Car B **Car C**	 **Y**
Which car stops?	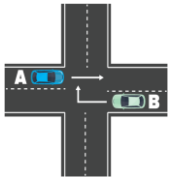	Car A **Car B** Car C	 **Y**
This sign warns of:	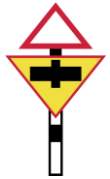	Cross road ahead. Rail and level crossing ahead. **Stop or give way sign ahead.**	 **Y**
At this sign I should:	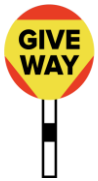	Stop and give way to traffic coming from my right. **Slow down and proceed if there is no crossing traffic.** Stop and proceed when the road is clear on both sides.	 **Y**
This sign warns of:	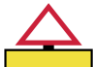	A mountainous area ahead.	

	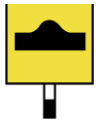	**A hump in the road ahead.** Large waves in the river ahead.	**Y**
This sign regulates that:	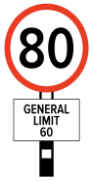	Speed limit on this road is 60 km/h Speed limit on this road is between 60 km/h and 80 km/h. **Speed limit on this road is 80 km/h**	 **Y**
This sign is:	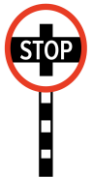	A danger warning sign **A regulatory sign** An informative sign	 **Y**
This sign is:	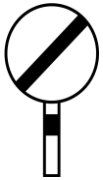	A carriageway marking. **An informative sign** A danger warning sign	 **Y**
The warning sign of a broken down vehicle is:		The driver waving to the other road users. The flashing of indicators. **The red reflective triangle.**	 **Y**
On meeting an abnormal load vehicle under escort :		**I should slow down and exercise caution** I should sound my horn and flash my lights to alert him of my presence I should do nothing	**Y**
When riding a motorcycle you must wear:		A pair of cycle clips. A pair of sun glasses.	

		A crash helmet	**Y**
When turning left at a robot controlled intersection I should :		**Yield to pedestrians to go through** Give right of way to traffic from the right Sound the horn.	**Y**
When an oncoming vehicle lights are on bright beam, what do you do?		Pull down the sun visor. **Slow down and look slightly to the left.** Switch spot lights on.	 **Y**
Which car stops?	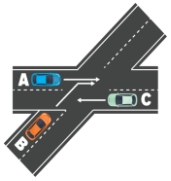	Car C Car A **Car B**	 **Y**
Which car goes last?	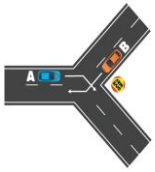	**Car B** Car A Car C	**Y**
In rural areas, where traffic is not controlled, you should give precedence to:		Traffic from the road on the right. To all crossing traffic. **Traffic already in the intersection regardless of which side it is coming from.**	 **Y**
The minimum legal age at which an applicant can learn to drive is:		Eighteen years old. Any age. **Sixteen years old.**	 **Y**

4	At an uncontrolled intersection, I should give right of way to:		Oncoming traffic. Traffic approaching from a road on the left. **Traffic approaching from a road on the right.**	**Y**
	I may not overtake:		**On a blind rise.** When travelling on four lane traffic. Near the post office.	**Y**
	This sign indicates that		Cyclists may not proceed beyond this **Both cyclists and pedestrians are prohibited beyond this sign.** Pedestrians find alternative route with their bicycles	**Y**
	At this sign I should:	STOP	**Stop, and wait until the road ahead is clear on both sides.** Give right of way to vehicles from the left Give right of way to vehicles from the right	**Y**
	A yellow line on the left hand side of the road:		May not be crossed under any circumstances. **May be crossed to overtake traffic which is turning to the right.** May be crossed to overtake slow traffic.	**Y**
	This sign means:		Red Cross station ahead. Cross road ahead. **Railway level crossing.**	**Y**
	This sign means:		Hospital ahead.	

	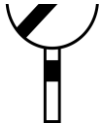	No entry. **Speed de-restriction.**	Y
This sign indicates, I may:	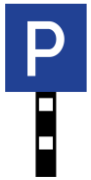	Expect to find a 'Lay-By' ahead. **Park my vehicle.** Not park my vehicle.	Y
At this sign I would:	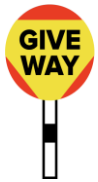	Disengage gears. Sound my hooter. **Proceed with caution and stop if necessary.**	Y
I must never change direction until I have:		Flashed my headlamps. Sounded my hooter. **Indicated my intention and ascertained that the road is clear.**	Y
I must take a habit of never setting my vehicle in motion until I have:		Checked the rear view mirror. Checked the petrol. **Checked for children and animals around.**	Y
Which car is not breaking the law?	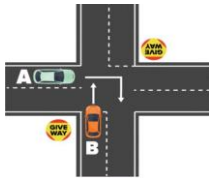	Car B **Car A** Car C	Y
Which car stops?	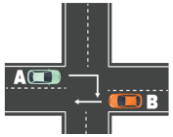	**Car A** Car B	Y

		None	
Which car has right of way?		Car B **Car A** The fastest	 **Y**
Which car has no right of way?		**Car A** Mercedes Benz Car B	**Y**
When filling my tank with petrol, I should:		Engage in reverse gear. **Switch off the engine.** Close the choke.	 **Y**
When travelling at 75km/h I must leave a gap of:		Four vehicle lengths. Seven vehicle lengths **Five vehicle lengths**	 **Y**
When turning right at an intersection, I must :		Hoot. Give way to persons within the pedestrian crossing. **Give way to oncoming traffic**	 **Y**
I may dip my head lamps:		When approaching a hospital. When approaching a railway level crossing. **For oncoming traffic.**	 **Y**

	The general driving rule in Zimbabwe's highway code is		Common sense **Drive on the left within your lane** Drive on the left beyond yellow line if there is congestion	 **Y**
	Which is not the correct robot light sequence?		Red, Green, Amber Green, Amber, Red. **Amber, Green, Red.**	 **Y**
	The correct position of a motor cycle on the road is		Right of lane Left of lane **Middle of lane.**	 **Y**
	The rider of a motor cycle has right to		**Use of a full lane** Overtake from any side as he or she wishes Weaving in and out where road space permits	**Y**
	A person riding a motorbike must wear		Mine helmet Any cap **A crash helmet**	 **Y**
	When approaching this sign:		I should not worry because it is not one of the known road signs **I am being warned the hazard ahead is of a variable nature** It is a surprise sign because you have just passed a hazard	 **Y**
5	Which car stops?		**Car A**	**Y**

		Car B Car C	
Which car is not breaking the law?	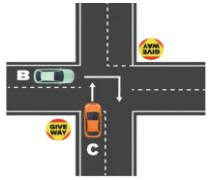	Car A Car C **Car B**	Y
This sign indicates?	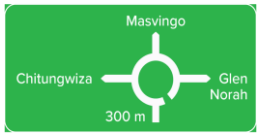	**Direction** 4 way stop A near-complete round about ahead	Y
Driving instructor is exempted from wearing a safety belt		When carrying learner drivers **When conducting driving lessons** Only when reversing	Y
A learner driver is allowed to carry passengers		When he is in the company of qualified instructor If the passengers are learner drivers **Never.**	Y
Which is the correct way to negotiate a right turn?		Maintaining a firm position in the lane centre **Moving far to the right as possible within your lane** Moving far to the left as possible within your lane	Y
A double continuous white line with a broken line in the center of a road may:		Be crossed if the road ahead is clear **Not be crossed.**	Y

		Be crossed only on busy highways	
This road sign is	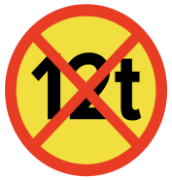	**For information purposes only** Related to trucks only Of regulatory effect	**Y**
Which car goes last?	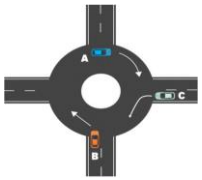	Car A Car B **Car C**	 **Y**
This road sign means	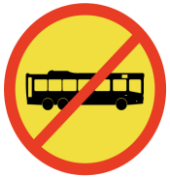	**Buses are being regulated** Buses are being warned Buses are being informed	**Y**
In which circumstances would a driver proceed against a red robot?		Very late at night **When directed by a police officer** When there is a red filter arrow	 **Y**
This road sign means	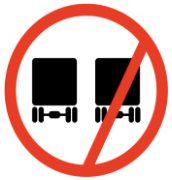	Overtaking prohibited Heavy goods vehicles may not overtake **Heavy goods vehicles may not overtake another goods vehicle**	 **Y**
This road sign means	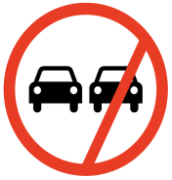	**Overtaking prohibited** Overtaking by light vehicles prohibited Light vehicles may not overtake one another	**Y**

To drive a public service vehicle one needs		Registration book, defensive driving certificate and 5yrs driving experience **Defensive driving certificate, 5yrs driving experience & medical certificate** Defensive driving certificate, insurance and 5yrs driving experience	**Y**
Which car stops?	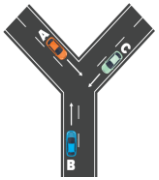	Car B **Car C** Car A	**Y**
Which car moves last at this intersection?	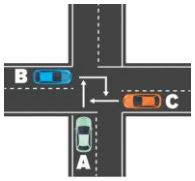	Car B **Car A** Car C	**Y**
Which car goes last?	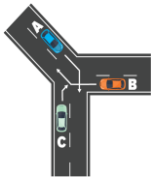	**Car C** Car B Car A	**Y**
To drive an agricultural tractor in Zimbabwe, the minimum age required is:		Sixteen years Nineteen years. **Eighteen years.**	**Y**
When changing lanes you		Signal, change lane, check blind spot **Signal, check blind spot, change lane** Change lane and signal after	**Y**
Hand signals should be used		By learner drivers only	

			To emphasize the driver's intention Only when turning right	Y
	In Zimbabwe's Highway code the general rule is to		**Overtake on the right** Overtake from between lanes if possible Overtake from which ever side is safer	Y
	The colours of an 'L-plate' are		White on red background Red on yellow background **Red on white background**	Y
	When approaching a tunnel or a flyover, I must pay attention to:		Height and length restriction **Height and width restriction** Height and weight restriction	Y
	This road sign indicates:	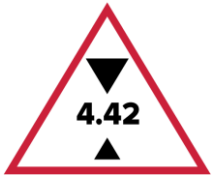	Weight restriction Width restriction **Height restriction**	Y
	You see a person being knocked unconscious in a road accident. What action do you take?		Call the ambulance **Check for clear breathing** Report to the police as soon as possible	Y
6	When in a straight ahead lane at an intersection I am allowed to:		Turn without indicating **Go straight**	Y

		Change lanes without checking blind spots.	
At a four way junction which car goes first?		The car on the left The car on the right **The first car to stop whether on the right or left**	 **Y**
A speed derestriction sign means I may:		Do not exceed the stated speed **Exceed previous speed limit** Not exceed a speed of 130km/h	 **Y**
When meeting a breakdown vehicle flashing its beacon lights I must:		Pull off the road completely Keep to the extreme left and pass as fast as possible. **Proceed with caution**	 **Y**
When I intend to stop on the road I must:		Slow down check my rear view mirrors and stop. **Slow down, check mirror, indicate intention, pull off the road and stop** Flash my hazards and apply emergency brakes	 **Y**
The position of a motor cyclist travelling on a highway in rural areas is		Extreme left of lane **Centre of lane** Extreme right of lane	 **Y**
When approaching an animal drawn vehicle I must:		Blow my horn and pass **Slow down and pass on the safest side** Flash headlights and pass	 **Y**

How many passengers are permitted to be carried by a motor cycle with a side car attached?		**Two** One Three	**Y**
You may overtake:		On a blind rise. **Where there is a continuous line and a broken line on your side** When there are two lanes going opposite directions.	**Y**
What should you remember when approaching a pedestrian crossing?		Maintain your speed at 60km/h **Prepare to stop regardless that there are no pedestrians** Increase speed so that you pass quickly	**Y**
A vehicle turning right should		**Give way to oncoming traffic proceeding straight** Give way to pedestrians leaving the pavement Give way to cyclists going straight ahead	**Y**
A special medical certificate for public service vehicle drivers expires after:		**Twelve months** Eighteen months Five years	**Y**
At the age of 17 years a person is allowed to drive		**Light motor vehicles only** Minibuses and light cars Both heavy and light provided he/she is a holder of a class two driving licence	**Y**

A tractor drivers permit is issued to a person who is aged:		**18 and above before obtaining a licence** Anyone as and when it is required. Above 20 years who is not a holder of any licence	**Y**
A 'one way' sign is:		A danger warning sign A parking sign **An informative sign**	 **Y**
Hazard perception means:		**Reading a traffic situation well in advance** Following police instructions as may be necessary Obeying danger signs only.	**Y**
In well lit areas drivers are required to drive with		**Headlights on low beam and spot lights off.** Headlights on high beam and spot lights off Headlights and stop lights off.	**Y**
A learner driver is exempted from wearing a safety belt		When being driven by an instructor **When reversing** When driving at a constant speed of 60km/h	 **Y**
Being the first at an accident scene, what are you expected to do?		Observe from far away and contact V.I.D. **Render first aid and report to the nearest police.** Take pictures which will assist your report to the police.	 **Y**
At a give way sign		You give right of way to vehicles from your right	

			Slow down and give right of way to all cross traffic You stop and give right of way to all cross traffic	Y
	A dualised carriageway means		**2 lanes in one direction** 2 lanes in opposing directions with dividing strip Wide lanes	Y
	How far from a corner am I prohibited from parking my vehicle?		**7m** 17.5m 7.5m	Y
	When may one proceed against a one way sign?		In any emergency Never **When directed by police officer directing traffic**	Y
	Which car goes last?	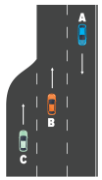	Car A **Car C** Car B	Y
	Which car goes last?	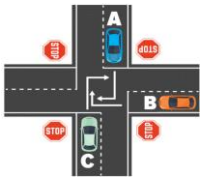	Car C **Car B** Car A	Y
7	Which car goes last?	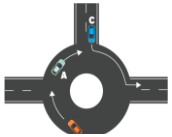	Car B Car A	

		Car C	**Y**
Which car goes last?		Car C **Car B** Car A	 **Y**
When approaching this sign I should:		Disengage gears. Engage high gear **Engage a lower gear**	 **Y**
When travelling behind another vehicle at night I must:		Switch on my spot lights and sidelights **Switch on dipped headlights** Switch on my full beam	 **Y**
You may legally block an intersection:		When you enter the intersection on the green light During rush hour traffic **Under no circumstances**	 **Y**
A transverse yield or stop line at a pedestrian crossing		**Has same effect** Has differing effect Is for confusing the learner driver	**Y**
At an uncontrolled intersection which car is breaking the law?		Car B **Car C** Car A	 **Y**

Which of the following vehicles is not subject to carrying a fire extinguisher?		A motor vehicle which is not yet registered A public service vehicle which is not carrying passengers **A motor cycle**	**Y**
A motor vehicle towing two trailers should carry		**6 breakdown triangles** 3 breakdown triangles 2 breakdown triangles	**Y**
Breakdown triangles should be placed within		20 - 45 meters from the nearest point of the breakdown vehicle **30 - 50 meters from the nearest point of the breakdown vehicle** 25 - 60 meters from the nearest point of the breakdown vehicle	**Y**
To drive a motor omnibus you must have reached the age of		Eighteen years. Twenty years and medically fit **Twenty- five years**	**Y**
Which car moves first at this intersection?	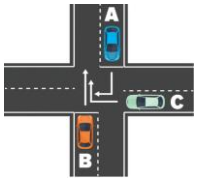	Car A **Car C** Car B	**Y**
At this sign	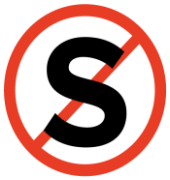	Previous speed is cancelled **Stopping is prohibited** Speeding is restricted	**Y**
When travelling at 75 km/h I must leave a gap of		Four vehicle lengths.	

		Seven vehicle lengths **Five vehicle lengths**	 **Y**
Which car stops?	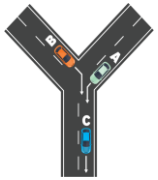	Car C **Car A** Car B	 **Y**
Which of the following vehicles does not need reverse gears?		A tractor towing two trailers **A motor cycle** A combine harvester in a field	 **Y**
Which car is breaking the law?	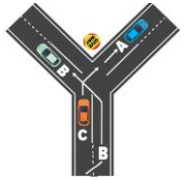	Car A Car C **Car B**	 **Y**
Into which grouping of road signs does this sign fall?	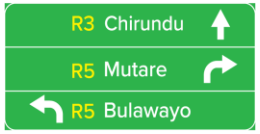	A location sign **A direction sign** 3 way road sign	 **Y**
This road sign	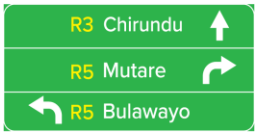	Is for warning **Is for information** Has a regulatory effect	 **Y**
If involved in a serious accident I must		Report to hospital within the next 24 hours Report to police within 48 hours	

			Report to police as soon as possible, or within 24 hours.	**Y**
	This sign indicates	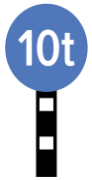	Height restriction **Weight restriction** Speed restriction	 **Y**
	Seeing this sign, I would	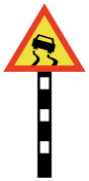	Increase my speed if there is no congestion **Reduce speed** Park my car because the ground is wet	 **Y**
	How many classes of driver's licences do we have in Zimbabwe?		**Five** Four Six	**Y**
	When driving at 120km/h your total stopping distance is?		80 meters 100 meters **130 meters**	 **Y**
	The reaction distance at 60km/h is?		12.4 meters 5.6 meters **8.3 meters**	 **Y**
8	How many beer drinks should one consume before driving?		One Two	

		Never	**Y**
What do you do on hearing an ambulance approaching sounding special warning device?		Move as fast as possible **Move out of its course and stop** Move slowly on the left side	 **Y**
What time should persons driving on the road switch on their headlights?		**Between 5:30pm and 6:30am** Between 5:30am and 6:30pm Any convenient time	**Y**
A pedal cyclist is allowed to carry a maximum weight of?		90kg **40kg** 25kg	 **Y**
When you are driving and feel sleepy, what must you do?		Maintain a slow speed **Move off the road and rest** Maintain a high speed	 **Y**
At what speed must you approach a cross road, corner, bridge, sharp turn or steep descent?		40km/h 60km/h **Safe speed**	 **Y**
This sign indicates		Road narrows centrally Road narrows to the right **Road narrows to the left**	 **Y**

This sign warns of	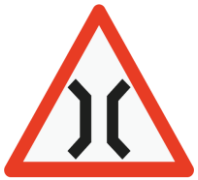	Side road ahead **Narrow bridge ahead** A grid ahead	**Y**
The maximum speed limit of heavy vehicles towing two trailers on wide tarred road is?		**80km/h** 40km/h 120km/h	**Y**
Your steering wheel must not have more than _____ of free play?		90 degrees 30 degrees **45 degrees**	**Y**
Heavy vehicles should have the following reflectors		White in front and red at the rear White in front and amber at the rear **White in front and red and yellow chevron pattern at the rear**	**Y**
This sign means	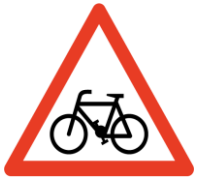	Give way to cyclists Cyclists to yield right of way **Danger of cyclists ahead**	**Y**
Which car goes first?	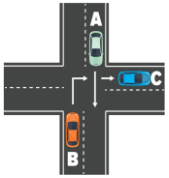	Car B **Car A** Car C	**Y**
Which car goes last?	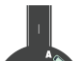	Car C	

	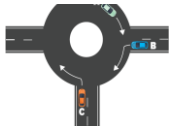	**Car B** Car A	**Y**
Which car has right of way?	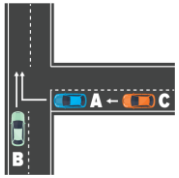	Car B **Car A** Car C	**Y**
This traffic light regulates that	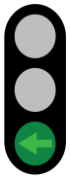	Traffic turning to the right may filter if the road is clear **Traffic turning to the left may filter if the road is clear** Traffic going straight may proceed if road is clear	**Y**
Which statement is true about double prohibition lines?	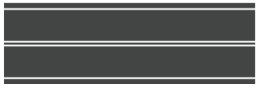	Can only be crossed if necessary These lines may be crossed if the vehicle in front of you is moving slowly **Overtaking on this portion of the road is prohibited**	**Y**
When approaching a rail-road level crossing, what must you do?	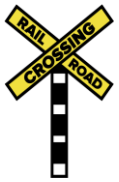	Increase speed Maintain speed **Reduce speed and be ready to stop**	**Y**
What is the maximum speed limit on wide tar roads?		There is no maximum speed limit 100km/h **120km/h**	**Y**
Which car stops?	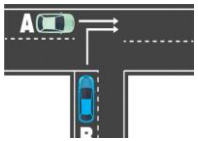	Either of the two **Car A**	

			Car B	Y
	What is the general speed limit in an urban area?		40km/h 80km/h **60km/h**	Y
	This sign regulates that		**An about turn is prohibited** A right turn strictly prohibited Previous U-turn permission cancelled	Y
	Which car has right of way?		Car A **Car B** Either A or B as long as it is safe to do so	Y
	What is the meaning of this sign?		Cyclist prohibited beyond the sign **Motorists warned of presence of cyclist ahead** Road reserved for cyclists only.	Y
	This sign warns of		Children on road ahead **Road works ahead** Pedestrian crossing ahead	Y
9	When stopping a motor vehicle on a road except in traffic, where will you stop?		On the extreme right of the road **On the extreme left of the road or in an authorized parking place** Stop in the middle if it is safe to do so	Y

At what age are cyclists not allowed to carry passengers?		50 years Over 18 years **Under 16 years**	 **Y**
Who is required to wear a crash helmet?		Cyclists only Motor cyclists only **Both of the above**	 **Y**
The insignia of a detour ahead warning sign is inside a		**A rectangle** A triangle A circle	**Y**
Passengers disembarking from a bus should:		**Wait until the bus takes off and then cross the road** Cross the road from rear or front of the bus Cross from whichever side is safe	**Y**
When approaching a flooded bridge what do you do?		You can cross only when driving a heavy vehicle **Do not attempt to cross** Engage low gear and proceed slowly	 **Y**
Which car goes first?	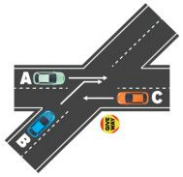	Car A Car C **Car B**	 **Y**
What is the meaning of this sign?	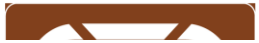	**Stadium ahead**	**Y**

	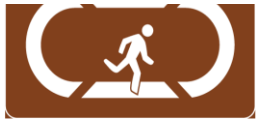	Warning presence of athletes Soccer match	
In an urban area, which car has the right of way?	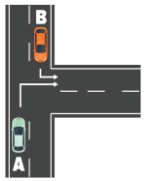	Car A **Car B** The one which enters the intersection first	**Y**
Which is a possible sequence of a robot?		Green, Red, filter arrow **Red, filter arrow, Green, Amber** Amber, Green, Red , filter arrow	**Y**
This sign regulates that:	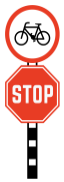	Vehicles should give right of way to cyclists **Cyclists should stop and give way to cross traffic** Stop and give way to cyclists from the right	**Y**
This sign regulates that:	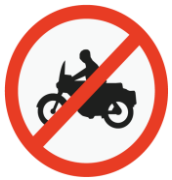	Give right of way to motor cyclist **Motor cyclist prohibited** Motor cycles without a pillion seat prohibited	**Y**
The sign warns of:	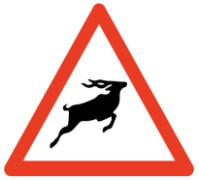	**Presence of wild animals crossing** Stray domestic animals crossing All kinds of animals crossing	**Y**
The sign warns of:	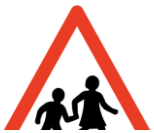	Presence of people crossing the road ahead Presence of friends crossing ahead	

	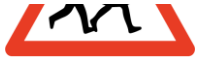	**Presence of children ahead**	Y
A driving school vehicle must have the following documents:		'L-plates' and driving instructor certificate **Certificate of fitness and comprehensive vehicle insurance** Dual brakes and vehicle licence.	Y
When approaching this sign I would:	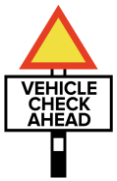	Be expected to check my vehicle **Slow down and expect to be stopped** Expect to see road works ahead	Y
This sign warns us of:	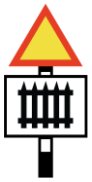	Rail level crossing ahead **Physical barrier ahead** A grid ahead	Y
This sign is a:	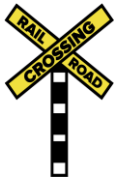	Danger warning sign. **A regulatory sign** An informative sign	Y
When parked on such an incline:	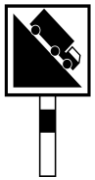	Engage lower gear, apply handbrake **Engage reverse, apply handbrake** Engage high gear and turn steering wheel towards the curb	Y
The lane you are travelling in suddenly end, in the setup below	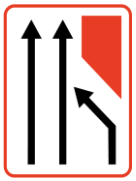	Road has been temporarily narrowed to the left Road has been temporarily narrowed to the right **Road has been temporarily narrowed to the centre**	Y

	At this sign I should:	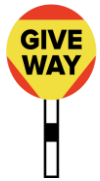	Slow down and proceed if there is no traffic **Slow down and give way to cross traffic** Stop and proceed when the road is clear on both sides.	Y
	The sign warns of:	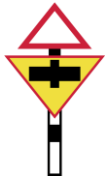	Cross road ahead **Give way sign or stop sign ahead** Rail and level crossing ahead.	Y
	A vehicle should be fitted with efficient reflectors of what colour?		**White at the front and red at the back** Amber at the front and red at the back White at the front and amber at the back	Y
	Which car moves second at this intersection?	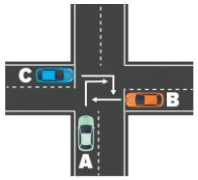	Car A **Car B** Car C	Y
	Warning reflective 'T' plate signs are fitted on a		**Towed trailer** Towed broken down motor vehicle Drawing motor vehicle	Y
10	This sign means	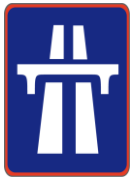	Bridge ahead **Dual carriage free way begins here** The road narrows ahead	Y
	This sign is a:	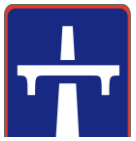	Sign of hard road ahead narrowing Flyover bridge ahead	

	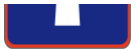	**Sign that a single carriageway freeway begins here**	**Y**
This sign warns us of:	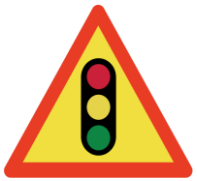	Rail level crossing ahead **Traffic light presence ahead** Malfunctioning traffic light ahead	 **Y**
Which car is NOT breaking the law assuming all vehicles are moving?	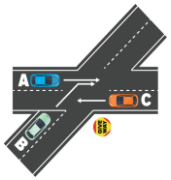	**Car A** Car C Car B	**Y**
What does this sign warn of?	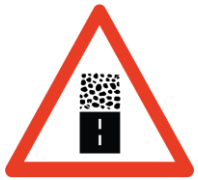	Bad tarred road ahead Road markings faded in the road ahead **Tarred road about to end and gravel road ahead**	 **Y**
When travelling in a bus:		You can dispose your litter through the window Dispose your litter under the seats **Hold on to your litter until you can dispose of it properly.**	 **Y**
When stopping a motor vehicle on a road except in traffic, where will you stop?		On the extreme right of the road Stop in the middle if it is safe to do so **On the extreme left of the road or in an authorized parking place**	 **Y**
This sign warns of:	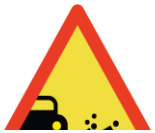	Danger to the right rear wheel Water pools in road ahead	

		Loose stones in road ahead	**Y**
Who is exempted from wearing a seat belt?		Learner driver **Driving instructor** Ambulance driver during the course of work	**Y**
Which car goes first?		**Car A** Car B Car C	**Y**
At this sign I am		**Warned of accident ahead** Warned of black spot ahead Warned of slippery road ahead	**Y**
Which statement is appropriate?		I may not wear a seatbelt where a vehicle has air bags I should pull down the sun visor when dazzled by headlights **There is road signage to warn of possibility of congestion**	**Y**
In an urban area, which car has NO right of way?		**Car A** The one which enters the intersection first Car B	**Y**
Which statement is true?		We have speed limit for gravel roads We have a clear legal driver's licence class for pedal cyclists. **Steering backlash not to exceed 12,5% of steering wheel circumference**	**Y**

Which car moves FIRST at this intersection?	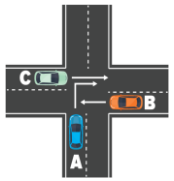	Car A Car C **Car B**	**Y**
Which statement is not appropriate?		Motor cycles are exempted from being fitted with a rearview mirror All motor vehicles must be fitted with rear view mirror(s) **Sun visors are mandatory for all motor vehicles**	**Y**
This sign regulates that:	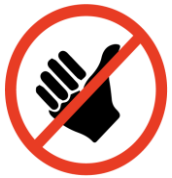	No stopping Hitch hiking allowed **Hitch hiking prohibited**	**Y**
The sign warns of:	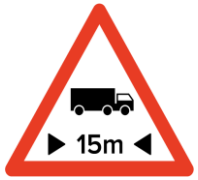	Width restriction warning Width restriction of 15m **Warns of length restriction of 15m**	**Y**
This sign is:	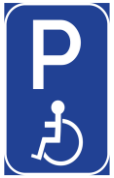	Seat reserved for disabled Lane reseved for disabled **Parking for vehicles of disabled**	**Y**
Holding a class 4 & 5 driver's licence means I am qualified to drive:		**Agricultural tractor and small car** Small car and coupe imp Small car and vintage vehicles	**Y**
This sign indicates that:	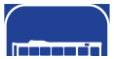	Buses may reverse	

		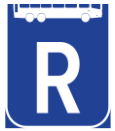	**Lane reserved for buses** Buses keep right	Y
	Which statement is true with regard to overtaking?		You must overtake if visibility is bad **You must not overtake in the face of oncoming traffic** You are prohibited from overtaking at night	Y
	This sign regulates that:	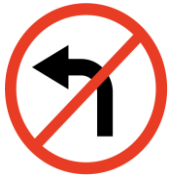	Cutting corners prohibited **Left turn not allowed** Sharp curve no longer applies	Y
	Which rule is not true for pedal cyclists?		Avoid towing or being towed Sit only on the saddle of your cycle **Never worry about keeping both feet on the pedal**	Y
	Warning reflective T plates sign are fitted on a		**Towed trailer** Towed broken down motor vehicle Drawing motor vehicle	Y
21	Which statement is not true?		**All road tests in Zimbabwe are strictly with manual vehicle** Heavy vehicles must have a net mass of 5000kg and above for road test purpose Dual footbrake pedals may be required for driving school vehicles	Y
	When approaching a give way sign:		I am obliged to stop before proceeding I am obliged to give way to traffic approaching the intersection on my right only	

		I may proceed with caution and without stopping provided there is no other approaching traffic	**Y**
Which statement is true?		Pedestrians enjoy right of way only at a pedestrian crossing A person pushing a wheelbarrow is a motorist **All motorists must be courteous to the old, disabled and children when using the roads**	**Y**
In rural areas where traffic is not controlled, I should give precedence to:		Traffic approaching from the road on the left Traffic approaching from the road on the right **Traffic already in the intersection regardless of which side it is coming from.**	**Y**
During rainy weather		**Make sure a vehicle is fitted with good tyres** Good hand brake is important Internal lights need to be functioning properly	**Y**
When approaching a narrow bridge, I must pay attention to:		Height restriction Length restriction **Width restriction**	**Y**
Whilst driving when do you take a mobile phone call?		Once you have stopped in a legally permitted place Whilst travelling in rural areas which do not have much traffic **If you are confident that your ability will not be compromised by the distraction**	**Y**
Which car stops?	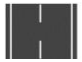	**Car B**	**Y**

	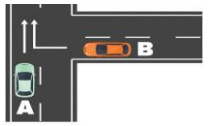	Car A	
Which car is breaking the law if both are moving?	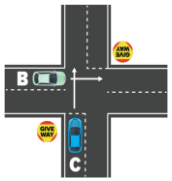	Car B **Car C** Both cars	 **Y**
A car sun visor provides a shield against		**Sun glare** Street lights Rain	**Y**
In which of the following situations should you never overtake cyclists?		When approaching right hand bend **Immediately before making a left turn** On approach to a round about	 **Y**
When in a straight ahead lane at an intersection I am not allowed to:		Turn without indicating **Turn at all** Turn without checking blind spots Turn without requesting	 **Y**
On approaching a narrow bridge I am allowed to		Flash my lights even for oncoming vehicles Overtake slow moving vehicles **Slow down and proceed with caution.**	 **Y**
A speed restriction sign means:		**Do not exceed the stated speed**	**Y**

		Drive below the stated speed Watch out for the police	
When I intend to stop on the road I must:		Check blind spots and brake hard Flash my hazard lights **Slow down, check the rear view mirror, pull off the road and stop**	**Y**
At a rail level crossing with open booms a heavy vehicle driver should		Quickly cross the railway **Stop, look both sides and cross when safe** Stop and look to the right	**Y**
The purpose of the parking brake is to		**Keep the vehicle stationary** Keep the vehicle stationary on a gradient only Slow the vehicle down	**Y**
At a pedestrian crossing every driver must		Wave the pedestrians through Hoot when it is his turn to go **Wait patiently and proceed when appropriate**	**Y**
Fog lights are to be used		In dusty areas only **In heavy mist** At night	**Y**
A 'one way' sign is a		Warning sign Danger sign	

			Command sign	**Y**
	All vehicles shall have		Red reflectors in front **White reflectors in front** Either red or white reflectors in front	 **Y**
	When driving a motor vehicle at 06.00am the vehicle must have its headlights lit.		**Yes** No Depends on day light	**Y**
	In a traffic circle, I shall indicate		**When going out** When going in When making a 'U' turn	**Y**
	A vehicle turning right should		Give way to window shopping pedestrians **Give way to oncoming traffic** Give way to pedestrians standing on the pavement.	 **Y**
	What is the legal maximum speed on a Zimbabwean highway?		120km/h for all vehicles Between 80 and 120 km/h on all roads. **120km/h for light vehicles and 80km/h for heavy vehicles**	 **Y**
22	When you are temporarily parked by the side of the road at night, you are to leave		Your headlights on bright beam **Your tail lights and side lights on.** Your headlamps on low beam	 **Y**

When approaching an animal drawn vehicle		You blow your horn and pass quickly You flash your headlamps **You slow down and pass through the safer side**	 **Y**
You may overtake		On a blind rise. When there is a continuous white line **When there are two or more lanes going in the same direction**	 **Y**
You may drive without a safety belt		When you are driving slowly **When reversing** When you are driving very fast	 **Y**
The hooter is used:		To greet friends **In an emergency only** When there are animals in the road.	 **Y**
The sign indicates:	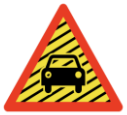	Rainy weather ahead Rainy area ahead **Reduced visibility in the road ahead**	 **Y**
When facing a red robot with an illuminated straight ahead Green arrow, I may:		**Proceed straight ahead** Turn right should I wish Not proceed	**Y**
We use heavy gears when		**Going uphill**	**Y**

		In muddy area only Starting from rest only	
Which is not true if we need to save on fuel?		Avoid heavy gears Avoid very high speeds **Gears and speed have nothing to do with fuel consumption**	**Y**
Vehicle pre-driving checks include		**Checking rear view mirrors are properly adjusted** Checking underneath and around the vehicle for animals and children Making sure we have carried the registration book	**Y**
Which car(s) has/have the right of way in this traffic circle?		Car A only Car B only **Both Car A and B**	**Y**
What must be avoided when raining?		Driving at high speed Reducing speed **Switching on wipers**	**Y**
In which circumstances would I proceed against a red robot?		When there is no approaching traffic When the road is clear on the right **When the green arrow is illuminated**	**Y**
A broken yellow line on the left hand side of the road indicates:		**It may be straddled to overtake traffic which is turning right** It may be straddled to overtake cyclists	**Y**

		It may not be straddled	
A motor vehicle may tow		Any number of trailers A vehicle of any size if it is able **A vehicle only if it has good brakes**	 **Y**
If involved in a serious accident, I must:		**Report to the police within 24 hours** Report to a hospital or fire brigade Report to the police within 48 hours	**Y**
Which car stops?	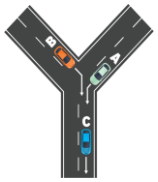	**Car A** Car B Car C	**Y**
Which car moves last at this intersection?	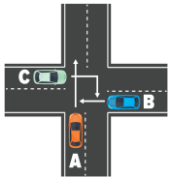	Car C Car B **Car A**	 **Y**
Which car goes last?	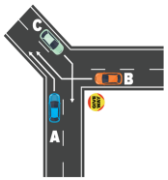	Car C **Car B** Car A	 **Y**
A clutch is used to:		Increase vehicle speed Decrease vehicle speed **Avoid noise when gear changing.**	 **Y**

	Diverging lanes means		Two lanes becoming one **One lane becoming two** A road off a roundabout	 **Y**
	Hazard perception means		Following directions of police officers Obeying traffic signals **Reading a traffic situation in advance**	 **Y**
	When you see a rabbit crossing the road in the rural areas, you:		Increase speed to run it over **Reduce speed and stop when necessary** Flash your headlamps and hoot	 **Y**
	A weight restriction is usually associated with		**Bridges capacity on weight** Wet roads capacity on speed Strip roads	**Y**
	A blind spot on a road is a part of the road		Directly in front of where the vehicle is moving towards **Not covered by rear view mirror** Where visibility is poor due to mist	 **Y**
23	When a vehicle starts skidding, I should		Brake harder Increase speed **Release brakes**	 **Y**
	You are going to reverse but you are not sure the area is clear. You should		Assume it is clear and reverse anywhere	

		Check only the rear view mirrors **Get out of the car and check**	 **Y**
You come across stray animals on the road. You ..		Flash your headlights when passing Sound horn to alert them **Drive past slowly and give them plenty of room**	 **Y**
When towing caravan trailers safest mirrors to use are?		**Extended arm side mirrors** Interior wide angle mirrors Ordinary mirrors	**Y**
When overtaking a bike rider in windy weather give more room because		He may accelerate **He can be blown off course** He may not see you	 **Y**
To facilitate easy movement going uphill you have to		**Select lower gear** Select highest gear Accelerate	**Y**
Engine braking effect is felt when you		**Select low gear** Select neutral You apply your handbrake	**Y**
When going down a long descent, keeping clutch down too long can cause		More fuel consumption Brake overheating	

		Car can loose control	**Y**
This sign indicates:		**Portion of road is set aside for pedestrians and pedal cyclists** Portion of road set aside for motor cyclists and pedestrians Pedal cyclists and pedestrians should yield right of way	**Y**
Labelling on abnormal load vehicle reads		Abnormal vehicle **Abnormal load** Abnormal size vehicle	**Y**
Abnormal load vehicles		**Must have escort** May not have escort Must have red flash beacon light	**Y**
You are waiting behind a cyclist at a traffic light. When it changes, you should..		Beep your hooter a drive through before the cyclist does Try to move before the cyclist does **Allow cyclist room and time to move**	**Y**
The reaction distance increases because of ...		**Old age** Engine speed Spongy brakes	**Y**
When approaching a traffic light that has been green for long		Accelerate quickly Maintain your speed **Be prepared to stop**	**Y**

When should a cellphone be used during driving:		In an emergency When traffic density is low **Never**	 **Y**
This sign warns of:		Dual carriageway ahead **Two way carriageway** One way street	 **Y**
When meeting a breakdown vehicle flashing its beacon light every driver must		Pull off the road completely Keep to the extreme left and pass as fast as possible **Slow down and proceed with caution.**	 **Y**
How many passengers are allowed to be carried in a vehicle being driven by a learner driver?		Two The instructor and one other **No passengers**	 **Y**
What should be remembered when approaching a pedestrian crossing?		Maintain constant speed **Pay special attention to pedestrians** Increase speed	 **Y**
At the age of 17 years a person can drive motor vehicles classes of		Heavy vehicles **Light motor vehicles** Agricultural tractors	 **Y**

	At night, in well lit areas, drivers should drive with		Headlamps on high beam Spot lights on **Headlamps on low beam**	Y
	An accident has just happened, you being the first at the scene, what are you expected to do?		Render first aid and drive away **Render first aid and report to the nearest police** Observe from afar and phone the roads department.	Y
	When stopping a motor vehicle on a road except in traffic, where will you stop?		On the extreme right of the road Stop in the middle if it is safe to do so **On the extreme left of the road or in an authorized parking place**	Y
	When following a heavy box body goods vehicle, avoid following closely so as.		To avoid thrown litter To be seen by crossing animals **To allow safe overtaking and to be visible**	Y
	...to move forward from behind a parked vehicle?		Apply signal **Use all the mirrors, exercise caution and drive off.** Just check your blind spot	Y
24	This traffic light regulates that:		Traffic turning to the right may filter if the road is clear **Traffic turning to the left may filter if the road is clear** Traffic going straight may proceed if road is clear	Y
	Which statement is true about Double Prohibition lines?		No vehicle may at anytime be driven on the left hand side of this line	

	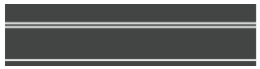	Can not be crossed at anytime **No vehicle may at anytime be driven on the right hand side of this line**	 **Y**
When approaching a level crossing, what must you do?	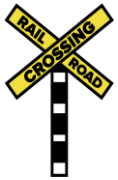	Increase speed **Reduce speed and be ready to stop** Maintain speed	 **Y**
What is the maximum speed limit on wide tar roads?		There is no maximum speed limit 100km/h **120km/h**	 **Y**
Which car stops?	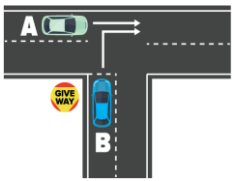	Either of the two Car A **Car B**	 **Y**
What is the general speed limit in an urban area?		40km/h 80km/h **60km/h**	 **Y**
This sign regulates that:	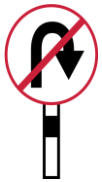	**An about turn is prohibited** Roundabout ahead Vehicles allowed to turn to the right only	**Y**
When approaching this sign I should:	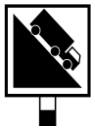	Disengage gears. Engage high gear	

		Engage lower gear	**Y**
When travelling behind another vehicle at night I must:		Switch on my spot lights and sidelights **Switch on dipped headlights** Switch on my full beam	 **Y**
Which is the correct robot light sequence?		**Amber, Red, Green** Red, Amber, Green Green, Red, Amber	**Y**
A continuous white line in the centre of the road:		May cross if there is no oncoming traffic May be crossed in a rural area and game parks **May not be crossed under any circumstances.**	 **Y**
At this intersection which car would be breaking the law?	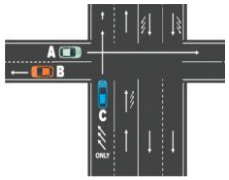	Car B **Car C** Car A	 **Y**
Which of the following vehicles is not subject to carrying a fire extinguisher?		**A pedal cycle** A motor vehicle which is not yet registered A public service vehicle which is not carrying passengers	**Y**
A motor vehicle towing two trailers should carry:		**6 breakdown triangles** 3 breakdown triangles 2 breakdown triangles	**Y**

Breakdown triangles should be placed within		20 - 45 meters from the nearest point of the breakdown vehicle **30 - 50 meters from the nearest point of the breakdown vehicle** 25 - 60 meters from the nearest point of the breakdown vehicle	**Y**
To drive a Taxicab you must have reached at least the age of:		Twenty years and medically fit Twenty-five years and medically fit **Twenty-one years and medically fit**	**Y**
Which car moves SECOND at this intersection?	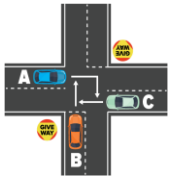	**Car A** Car C Car B	**Y**
At a robot controlled intersection where you have stopped over pedestrian crossing lines, do you:		Reverse the vehicle **Stay where you are** Decide to carry on in order not to obstruct	**Y**
When temporarily parked by the side of the road at night, one must leave:		Your headlights on bright beam **Your tail lights and side lights on.** Your headlamps on low beam	**Y**
When approaching an animal drawn vehicle:		You blow your horn and pass quickly You flash your headlamps **You slow down and pass through the safer side**	**Y**

	You may overtake:		On a blind rise. When there is a continuous white line **When there are two or more lanes going in the same direction**	**Y**
	You may drive without a safety belt:		When you are driving slowly **When reversing** When you are driving very fast	**Y**
	The hooter is only used:		When there are animals in the road. To greet friends **When brakes suddenly fail and there is an accident danger.**	**Y**
	A weight restriction is usually associated with		**Bridges capacity on weight** Wet roads capacity on speed Strip roads weight capacity	**Y**
	A blind spot on a road is a part of the road		**Not covered by rear view mirror** Where visibility is poor due to mist Directly in front of where the vehicle is moving towards	**Y**
25	When approaching this sign I am expected to:		Engage brakes continuously **Engage low gear** Engage high gear	**Y**
	Which car goes first?		**Car A**	**Y**

	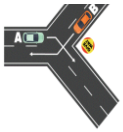	Car B Car C	
At this sign I should:	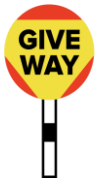	Stop and give way to cross traffic **Slow down and proceed if there is no traffic** Stop and proceed when the road is clear on both sides.	**Y**
This sign warns of:	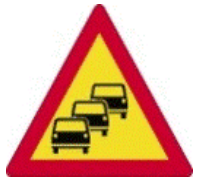	Many vehicles following behind A pile up accident **Possibility of congestion on road ahead**	**Y**
In case of a rear wheel tyre burst, I		Apply foot brakes immediately **Avoid braking completely and control the steering whee** Do whatever comes to mind	**Y**
What are the colours of a private vehicle registration plates?		Red on white background Black on white background **Black on yellow background**	**Y**
When travelling at high speed on a main road, I signal		at least 50m before I turn **at least 100m before I turn** at least 7,5m before I turn	**Y**
Direction arrows used in conjunction with prohibition lines on a road surface:		Are for information purposes only Relate to taxi drivers only	

		Have a regulatory effect	**Y**
Which car stops?	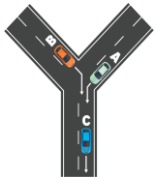	**Car A** Car B Car C	**Y**
Which car moves last at this intersection?	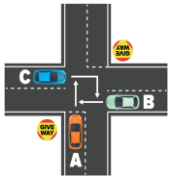	**Car A** Car B Car C	**Y**
Which car goes last?	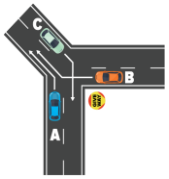	Car C **Car B** Car A	**Y**
A clutch is used to		Increase vehicle speed Decrease vehicle speed **Avoid noise when gear changing.**	**Y**
Converging lanes means		**Two lanes becoming one** One lane becoming two A road off a roundabout	**Y**
Hazard perception means		Following directions of police officers Obeying traffic signals **Reading a traffic situation in advance**	**Y**

When you see an animal in the road you		Increase speed to run it over **Reduce speed and stop when necessary** Flash your headlamps and hoot	 **Y**
What is the incorrect sequence of a robot?		**Green, Red, Amber** Amber, Red, Green Red, Green, Amber	**Y**
In an urban area, which car has the right of way?	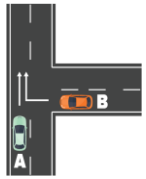	Car A **Car B** The one which enters the intersection first	 **Y**
Animal drawn vehicles must always have		Proper working headlights Working tail lights **Reins and a leader**	 **Y**
When stopping a motor vehicle on a road except in traffic, where will you stop?		On the extreme right of the road Stop in the middle if it is safe to do so **On the extreme left of the road or in an authorized parking place**	 **Y**
How far from a corner are you forbidden to stop your vehicle?		**7m** 7.5m 10m	**Y**
When under the influence of drugs or alcohol what must you do?		Drive slowly to a safe place	

			Stay off the road Drive on the extreme left of the road	Y
	The insignia of a command sign is:		A triangle A rectangle **A circle**	 Y
	On which side must you overtake animals which are being led:		Left hand side Right hand side **Whichever side is safe**	 Y
	What are the directions given by fixed or flashing amber robot at an intersection?		Give precedence to all cross traffic **Give precedence to all vehicles coming from the right** Give precedence to vehicles coming from the left	 Y
	Which car goes first?	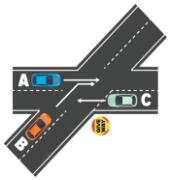	Car A **Car B** Car C	 Y
26	When traveling at 60km/h, what distance should you leave between your vehicle and the vehicle in front?		6 vehicle lengths 5 vehicle lengths **4 vehicle lengths**	 Y
	When a fire engine, ambulance or police vehicle approaches sounding its special warning device, what		Move as fast as possible	

		Move out of its course and stop Move slowly on the left side	**Y**
What time should persons driving on the road switch on their headlights?		**Between 5:30pm and 6:30am** Between 5:30am and 6:30pm Any convenient time	**Y**
If you are dazzled by the light of other vehicle, what must you do?		**Dip, get out of the way and slow down** Retaliate Increase your speed	**Y**
When you are driving and feel sleepy, what must you do?		Maintain a slow speed **Move off the road and rest** Maintain a high speed	 **Y**
All vehicles shall have:		Red reflectors in front **White reflectors in front** Either red or white reflectors in front	 **Y**
The law says when driving a motor vehicle at 6.00am the vehicle must have its headlights lit:		**Yes** No Depends on day light	**Y**
In a traffic circle, I shall indicate:		**When going out** When going in	**Y**

		When making a 'U' turn	
A vehicle turning right should		Give way to window shopping pedestrians **Give way to oncoming traffic** Give way to pedestrians standing on the pavement.	 **Y**
What is the legal maximum speed on a Zimbabwean Highway?		120km/h for all vehicles Between 80 and 120 km/h on all roads. **120km/h for light vehicles and 80km/h for heavy vehicles**	 **Y**
Which car goes last?	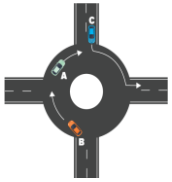	Car B Car A **Car C**	 **Y**
Which car goes last?	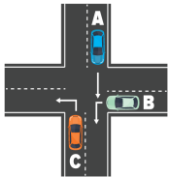	Car C **Car B** Car A	 **Y**
What must you do before you change direction?		Signal my intention when turning left only Signal my intention when turning right only **Signal my intention before acting and see that the road is clear before changing direction**	 **Y**
This sign regulates:	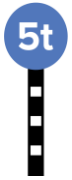	Time restriction Speed restriction **Weight restriction**	 **Y**

This sign regulates that:	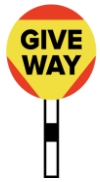	Vehicles should give precedence to traffic oncoming from the road on the right Vehicles should give precedence to traffic coming from the left **Vehicles should give precedence to all cross traffic**	**Y**
When travelling at 75km/h I must leave a gap of:		Four vehicle lengths. Seven vehicle lengths **Five vehicle lengths**	**Y**
Which car goes last?	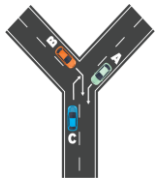	Car C **Car A** Car B	**Y**
Which car gives right of way?	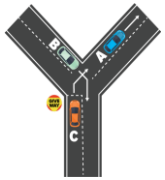	Car A **Car C** Car B	**Y**
When in a straight ahead lane at an intersection I am not allowed to:		Turn without indicating **Turn at all** Turn without requesting Turn without checking blind spots	**Y**
At a bridge, I am not allowed to:		**Overtake slow moving vehicles** Slow down and check the road ahead Dip my lights even for oncoming vehicles	**Y**

A speed restriction sign means:		Do not exceed the stated speed Drive below the stated speed **Do not exceed the stated speed**	**Y**
When I intend to stop on the road I must:		Flash my hazard lights Slow down and stop **Slow down, check the rear view mirror and stop**	**Y**
At a rail level crossing with open booms a driver should		Quickly cross the railway **Look both sides and cross** Stop and look to the right	**Y**
The purpose of the parking brake is to		**Keep the vehicle stationary** Keep the vehicle stationary on a gradient only Slow the vehicle down	**Y**
At a pedestrian cross every driver must		A.Wave the pedestrians through B.Hoot when it is his turn to go **C.Wait patiently and proceed when appropriate**	**Y**