Support Vector Machines

G V V Sharma*

Contents

1	**Reflection**	1
2	**Optimization Problem**	1
3	**Solver**	2
4	**KKT Solution**	2
5	**Duality**	3
6	**Inseparable Data**	3

***Abstract*—This manual provides an introduction to SVM.**

1 Reflection

1.1 Find the distance of $\mathbf{x}_1 = \begin{pmatrix} 2 \\ 1 \end{pmatrix}$ from the line

$$\begin{pmatrix} 3 & 4 \end{pmatrix} \mathbf{x} + 5 = 0 \tag{1.1}$$

1.2 Show that the distance of the point $\mathbf{x}_1$ from the line

$$\mathbf{n}^T \mathbf{x} + c = 0, \quad \|\mathbf{n}\| = 1 \tag{1.2}$$

is

$$M = \left| \mathbf{n}^T \mathbf{x}_1 + c \right| \tag{1.3}$$

1.3 Find the reflection $\mathbf{x_2}$ of $\mathbf{x_1}$.

1.4 Define

$$f(\mathbf{x}) = \mathbf{n}^T \mathbf{x} + c \tag{1.4}$$

1.5 Compute $f(\mathbf{x_1})$ and $f(\mathbf{x_2})$. Comment.

* The authors are with the Department of Electrical Engineering, Indian Institute of Technology, Hyderabad 502285 India e-mail: gadepall@iith.ac.in.

2 Optimization Problem

2.1 Suppose $(\mathbf{x_1}, y_1)$ and $(\mathbf{x_2}, y_2)$ are i/o data for a system where $y_1, y_2 \in \{1, -1\}$. If you want to find $\mathbf{n}, c$ from the given dataset, how will formulate the equivalent optimization problem?
Solution: Consider the optimization problem

$$\max_{\mathbf{n},c} M \tag{2.1}$$

$$\text{s.t} \quad y_1 \left(\mathbf{x}_1^T \mathbf{n} + c \right) \geq M \tag{2.2}$$

$$y_2 \left(\mathbf{x}_2^T \mathbf{n} + c \right) \geq M \tag{2.3}$$

$$\|\mathbf{n}\| = 1 \tag{2.4}$$

2.2 The *signum* function is defined as

$$\text{sgn}(z) = \begin{cases} 1 & z > 0 \\ 0 & z = 0 \\ -1 & z < 0 \end{cases} \tag{2.5}$$

Show that

$$\text{sgn}(\mathbf{x}^T \mathbf{n} + c) = \text{sgn}(\mathbf{x}^T \mathbf{w} + d) \tag{2.6}$$

where

$$\mathbf{w} = \frac{\mathbf{n}}{M}, d = \frac{c}{M}, M > 0 \tag{2.7}$$

2.3 Show that (2.1)-(2.4) can be reformulated as

$$\min_{\mathbf{w},d} \frac{1}{2} \|\mathbf{w}\|^2 \tag{2.8}$$

$$\text{s.t} \quad y_i \left(\mathbf{x}_i^T \mathbf{w} + d \right) \geq 1 \tag{2.9}$$

Solution: From (2.7),

$$\mathbf{w} = \frac{\mathbf{n}}{M} \implies \|\mathbf{w}\| = \frac{\|\mathbf{n}\|}{M} \tag{2.10}$$

$$\implies M = \frac{1}{\|\mathbf{w}\|} \because \|n\| = 1 \tag{2.11}$$

Thus,

$$\max_{\mathbf{n},c} M = \max_{\mathbf{w},d} \frac{1}{\|\mathbf{w}\|} = \min_{\mathbf{w},d} \|\mathbf{w}\|. \tag{2.12}$$

Also, (2.2)-(2.3) become

$$y_i\left(\mathbf{x}_i^T\mathbf{w}+d\right)\geq 1 \tag{2.13}$$

3 Solver

3.1 Solve (2.8) using *cvxpy/cvxopt* for $\mathbf{x}_1 = \begin{pmatrix}2\\1\end{pmatrix}, y_1 = 1$ and $\mathbf{x}_2 = \begin{pmatrix}0.8\\-0.6\end{pmatrix}, y_2 = -1$.
Solution: From the given information, the constraints in (2.8) become

$$\begin{pmatrix}2 & 1\end{pmatrix}\mathbf{w}+d\geq 1 \tag{3.1}$$

$$\begin{pmatrix}0.8 & -0.6\end{pmatrix}\mathbf{w}+d\leq -1 \tag{3.2}$$

The following code results in

$$\mathbf{w}_{opt} = \begin{pmatrix}0.6 & 0.8\end{pmatrix}, d_{opt} = 1, \left\|\mathbf{w}_{opt}\right\|^2 = 1 \tag{3.3}$$

```
from cvxpy import *
import numpy as np

# x is array of datapoints stacked column
    wise [x1, x2, ... , xn]
x = np.array([
        [ 2.0, 0.8 ] ,
        [ 1.0, −0.6 ]
        ])

# y is matrix with labels stacked diagonally
y = np.diag([1,−1])

n=2 #no of datapoints
p=2 #no of parameters of each datapoint

d= Variable()
d_v = np.ones((p,1))*d
#broadcasted d into a vector d_v

w = Variable((p,1),nonneg=False)

#objective function
obj = Minimize(0.5*square(norm(w)))

#constraints
constraints = [((x@y).T)@w + y@d_v>= np
    .ones((n,1))]

Problem(obj, constraints).solve()
print("Minimum value of Cost function= ",
    obj.value)
print("Minima is at w = \n",w.value)
print("Minima is at d= ",d.value)
```

3.2 Provide a graphical representation for (2.8)

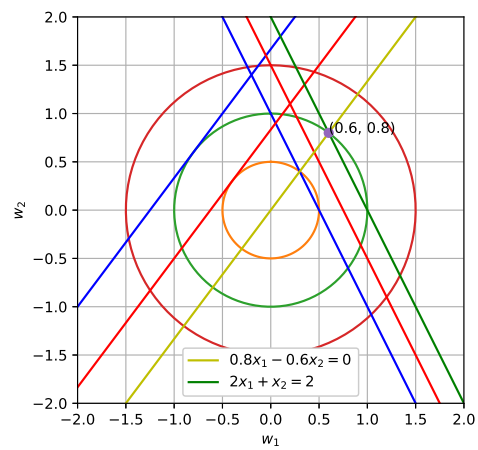

Fig. 3.2

Solution: The following code plots Fig. 3.2. The constraint lines in (3.1)-(3.2) are plotted for $d = 0, 0.5$ and 1. The circles $\|\mathbf{w}\|^2 = r^2$ are plotted for $r = 1, 2$ and 3. The smalles circle that satisfies the constraints is obtained when $d = 1$

```
wget https://raw.githubusercontent.com/
    gadepall/EE1390/master/manuals/svm/
    codes/svm_graph.py
```

4 KKT Solution

4.1 Show that the Lagrangian for (2.8) can be expressed as

$$L_p(\mathbf{w},\boldsymbol{\alpha},d) = \frac{1}{2}\|\mathbf{w}\|^2 - \boldsymbol{\alpha}^T\left(\begin{pmatrix}y_1\mathbf{x}_1 & y_2\mathbf{x}_2\end{pmatrix}^T\mathbf{w}+d\begin{pmatrix}y_1\\y_2\end{pmatrix}-\begin{pmatrix}1\\1\end{pmatrix}\right) \tag{4.1}$$

where

$$\boldsymbol{\alpha} = \begin{pmatrix}\alpha_1\\\alpha_2\end{pmatrix} \tag{4.2}$$

are the Lagrange multipliers.
Solution: The Lagrangian is given by,

$$L_p(\mathbf{w},\boldsymbol{\alpha},d) = \frac{1}{2}\|\mathbf{w}\|^2 - \sum_{i=1}^{2}\alpha_i\left\{y_i\left(\mathbf{x}_i^T\mathbf{w}+d\right)-1\right\} \tag{4.3}$$

which can be simplified to obtain (4.1)

4.2 Show that the stationarity condtion with respect to $\mathbf{w}$ yields

$$\begin{pmatrix}\mathbf{I} & -\begin{pmatrix}y_1\mathbf{x}_1 & y_2\mathbf{x}_2\end{pmatrix} & \mathbf{0}\end{pmatrix}\begin{pmatrix}\mathbf{w}\\ \boldsymbol{\alpha}\\ d\end{pmatrix} = 0 \tag{4.4}$$

Solution: From the stationarity condition

$$\nabla_{\mathbf{w}} L_p(\mathbf{w}, \boldsymbol{\alpha}, d) = 0 \tag{4.5}$$

$$\text{or,} \quad \mathbf{w} - \begin{pmatrix}y_1\mathbf{x}_1 & y_2\mathbf{x}_2\end{pmatrix}\boldsymbol{\alpha} = 0 \tag{4.6}$$

resulting in (4.4).

4.3 Show that the stationarity condition with respect to $\boldsymbol{\alpha}$ yields

$$\begin{pmatrix}\begin{pmatrix}y_1\mathbf{x}_1 & y_2\mathbf{x}_2\end{pmatrix}^T & \mathbf{0} & \begin{pmatrix}y_1\\ y_2\end{pmatrix}\end{pmatrix}\begin{pmatrix}\mathbf{w}\\ \boldsymbol{\alpha}\\ d\end{pmatrix} = \begin{pmatrix}1\\ 1\end{pmatrix} \tag{4.7}$$

Solution:

$$\nabla_{\boldsymbol{\alpha}} L_p(\mathbf{w}, \boldsymbol{\alpha}, d) = 0 \tag{4.8}$$

$$\implies \begin{pmatrix}y_1\mathbf{x}_1 & y_2\mathbf{x}_2\end{pmatrix}^T \mathbf{w} + d\begin{pmatrix}y_1\\ y_2\end{pmatrix} - \begin{pmatrix}1\\ 1\end{pmatrix} = 0 \tag{4.9}$$

after simplification resulting in (4.7)

4.4 Find the stationarity condition with respect to d.
Solution:

$$\nabla_d L_p(\mathbf{w}, \boldsymbol{\alpha}, d) = 0 \tag{4.10}$$

$$\implies \begin{pmatrix}y_1 & y_2\end{pmatrix}\boldsymbol{\alpha} = 0 \tag{4.11}$$

$$\text{or,} \quad \begin{pmatrix}\mathbf{0} & \begin{pmatrix}y_1 & y_2\end{pmatrix} & 0\end{pmatrix}\begin{pmatrix}\mathbf{w}\\ \boldsymbol{\alpha}\\ d\end{pmatrix} = 0 \tag{4.12}$$

4.5 Obtain a matrix equation for $\mathbf{w}$ and d.
Solution: (4.4) (4.7) and (4.12) can be stacked into a single matrix equation as

$$\begin{pmatrix}\mathbf{I} & -\begin{pmatrix}y_1\mathbf{x}_1 & y_2\mathbf{x}_2\end{pmatrix} & \mathbf{0}\\ \begin{pmatrix}y_1\mathbf{x}_1 & y_2\mathbf{x}_2\end{pmatrix}^T & \mathbf{0} & \begin{pmatrix}y_1\\ y_2\end{pmatrix}\\ \mathbf{0} & \begin{pmatrix}y_1 & y_2\end{pmatrix} & 0\end{pmatrix}\begin{pmatrix}\mathbf{w}\\ \boldsymbol{\alpha}\\ d\end{pmatrix} = \begin{pmatrix}0\\ 0\\ 1\\ 1\\ 0\end{pmatrix} \tag{4.13}$$

4.6 Find the optimal values of $\mathbf{w}$ and d by solving (4.13) using python.
Solution:

```
wget https://github.com/gadepall/EE1390/raw/
    master/manuals/svm/codes/svm_matrix.py
```

5 Duality

5.1 Substitute (4.4) and (4.12) in the primal function to obtain the Lagrangian (Wolfe) dual objective function L_D.
Solution: From (4.4)

$$\mathbf{w} = \begin{pmatrix}y_1\mathbf{x}_1 & y_2\mathbf{x}_2\end{pmatrix}\boldsymbol{\alpha} \tag{5.1}$$

$$\implies \mathbf{w}^T\mathbf{w} = \boldsymbol{\alpha}^T\begin{pmatrix}y_1\mathbf{x}_1^T\\ y_2\mathbf{x}_2^T\end{pmatrix}\begin{pmatrix}y_1\mathbf{x}_1 & y_2\mathbf{x}_2\end{pmatrix}\boldsymbol{\alpha} \tag{5.2}$$

$$\text{and } \boldsymbol{\alpha}^T\begin{pmatrix}y_1\mathbf{x}_1 & y_2\mathbf{x}_2\end{pmatrix}^T\mathbf{w} = \mathbf{w}^T\mathbf{w} \tag{5.3}$$

From (4.12),

$$\begin{pmatrix}y_1 & y_2\end{pmatrix}\boldsymbol{\alpha} = 0 \tag{5.4}$$

$$\implies \boldsymbol{\alpha}^T d\begin{pmatrix}y_1\\ y_2\end{pmatrix} = 0 \tag{5.5}$$

Substituting from the above in (4.1),

$$L_D(\boldsymbol{\alpha}) = -\frac{1}{2}\boldsymbol{\alpha}^T\begin{pmatrix}y_1\mathbf{x}_1^T\\ y_2\mathbf{x}_2^T\end{pmatrix}\begin{pmatrix}y_1\mathbf{x}_1 & y_2\mathbf{x}_2\end{pmatrix}\boldsymbol{\alpha} + \boldsymbol{\alpha}^T\begin{pmatrix}1\\ 1\end{pmatrix} \tag{5.6}$$

5.2 From (4.1), show that

$$L_p(\mathbf{w}, \boldsymbol{\alpha}, d) \le \frac{1}{2}\|\mathbf{w}\|^2 \tag{5.7}$$

5.3 Let f^* be the solution of (2.8). Show that

$$\min_{\mathbf{w},d} L_p(\mathbf{w}, \boldsymbol{\alpha}, d) \le f^* \tag{5.8}$$

5.4 Show that

$$L_D(\boldsymbol{\alpha}) = \min_{\mathbf{w},d} L_p(\mathbf{w}, \boldsymbol{\alpha}, d) \tag{5.9}$$

5.5 Show that

$$f^* = \max_{\boldsymbol{\alpha}} L_D(\boldsymbol{\alpha}) \tag{5.10}$$

$$s.t. \quad \boldsymbol{\alpha} \ge 0 \tag{5.11}$$

$$\nabla_d L_p(\mathbf{w}, \boldsymbol{\alpha}, d) = 0 \tag{5.12}$$

Solution:

```
wget https://github.com/gadepall/EE1390/raw/
    master/manuals/svm/codes/wolfe_dual.py
```

5.6 Verify the above result by theoretically solving (5.10).

6 Inseparable Data

6.1 Given $(\mathbf{x}_i, y_i), i = 1 \ldots n$ are i/o data for a system. If you want to find $\mathbf{w}, d$ from the given

dataset, how will you formulate the equivalent optimization problem by modifying (2.8)?
Solution: The desired expression is

$$\min_{\mathbf{w},d} \frac{1}{2}\|\mathbf{w}\|^2 \tag{6.1}$$

$$\text{s.t} \quad y_i\left(\mathbf{x}_i^T\mathbf{w}+d\right) \geq 1-\xi_i \tag{6.2}$$

$$\xi_i \geq 0 \tag{6.3}$$

$$\sum_i^n \xi_i \leq C \tag{6.4}$$

Note that C is also a parameter that needs to be given for estimating the parameters $\mathbf{w}, d$ of the SVM engine.

6.2 How will you classify the output y for a given input $\mathbf{x}$.
Solution:

$$y = \text{sgn}\left(\mathbf{x}^T\mathbf{w}+d\right) \tag{6.5}$$

6.3 Explain (6.1) through an example.

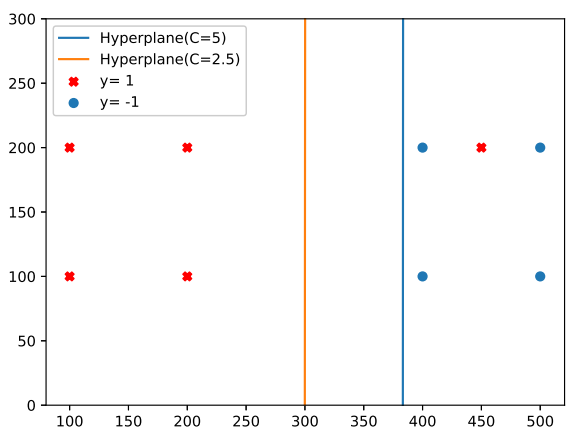

Fig. 6.3

Solution: The following code plots Fig. (6.3)

```
wget https://github.com/gadepall/EE1390/raw/
    master/manuals/svm/codes/svm_err.py
```

As can be seen, the position of the line separating the two sets is heavily dependent on C.

6.4 Modify (6.1) so that C doesn't appear as a constraint.
Solution: The desired expression is

$$\min_{\mathbf{w},d} \frac{1}{2}\|\mathbf{w}\|^2 + C\sum_i^n \xi_i \tag{6.6}$$

$$\text{s.t} \quad y_i\left(\mathbf{x}_i^T\mathbf{w}+d\right) \geq 1-\xi_i \tag{6.7}$$

$$\xi_i \geq 0 \tag{6.8}$$

6.5 Explain (6.6) through an example.

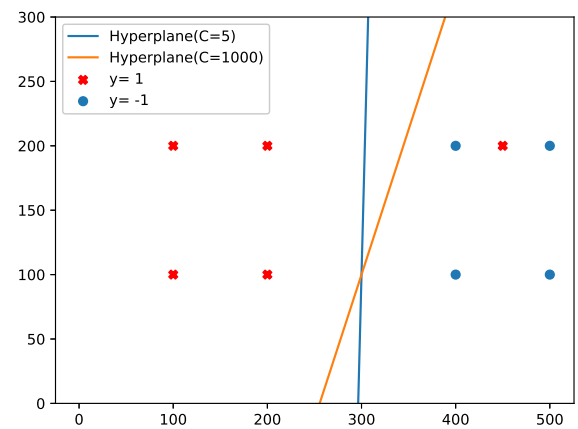

Fig. 6.5

Solution: The following code plots Fig. (6.5). It is obvious that the data set is separable regardless of the choice of C.

```
wget https://github.com/gadepall/EE1390/raw/
    master/manuals/svm/codes/svm_regular.
    py
```