1. if $x = 3$ is one root of the quadratic equation $x^2 - 2kx - 6$ then find the value of k
2. what is the HCF of smallest prime number and the smallest composite number
3. find the distance of a point $p(x, y)$ from the origin
4. In an AP,if the common difference $(d) = -4$,and the seventh term (a_7) is 4,then find the first term
5. what is the value of $(\cos^2 67°\text{-}\sin^2 23°)$
6. Given ΔABC ΔPQR,if $\frac{AB}{PQ}=\frac{1}{3}$ then find $\frac{ar\Delta ABC}{ar\Delta PQR}$
7. Given that $\sqrt{2}$ is irrotational,prove that $(5+\sqrt[3]{2})$ is an irrotational number
8.

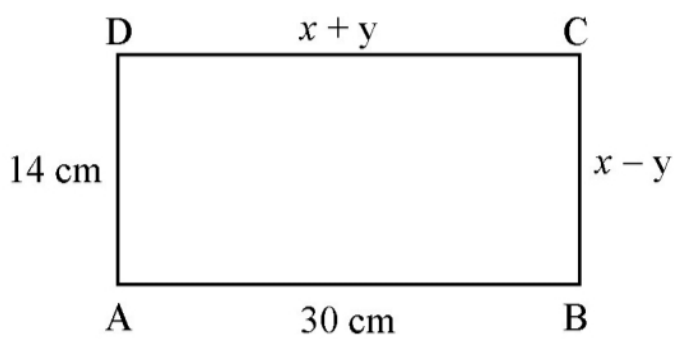

Figure 1: rectangular ABCD

In fig 1,$ABCD$ is a rectangule.Find the values of x and y

9. Find the sum of first 8multiples of 3
10. Find the ratio in which $p(4, m)$ divides the line segment joining the points $A(2, 3)$ and $b(6, -3)$.Hence find m
11. Two different dice are tossed together.find the probability;
    i) of getting a doublet
    ii) of getting a sum 10,of the numbers on the two dice
12. An integer is chosen at random between 1 and 100.find the probability that it is:
    i) divisible by 8

ii) not divisible by 8

13. Find HCF and LCM of 404 and 96 and verify that $HCF \times LCM =$ product of two given numbers

14. Find the zeros of the polynomial$(2x^4 - 9x^3 + 3x - 1)$.if two of its zeros are $(2 + \sqrt{+3})$ and $(2 - \sqrt{+3})$

15. If $A(-2, 1)$,$B(a, 0)$,$C(4, b)$ and $D(1, 2)$ are the vertices of a parallelogram ABCD,find the values of a and b.Hence find the length of its sides
(or)
If $A(-5, 7)$,$B(-4, -5)$,$C(-1, -6)$ and $D(4, 5)$ are the vertices of a quadrilateral,find the are of the quadrilateral ABCD

16. A plane left $30 minutes$ late than its scheduled time and in order to reach the destination $1500km$ away in time,it had to increase its speed by $100km/h$ from the usual speed.find its usual speed.

17. prove that the area of n equilateral triangle described on one side of the square is equal to half the area of the equilateral triangle described on one of its diadonal
(or)
If the area of two similar triangles are equal.prove that they are congruent

18. prove that the lengths of tangents drawn from an external point to a circle are equal

19. if $4 \tan \theta = 3$,evaluate$(\frac{4 \sin \theta - \cos \theta + 1}{4 \sin \theta + \cos \theta - 1})$
(or)
If $(\tan 2A) = \cot(A - 18°)$ where $2A$ is an acute angle, find the value of A.

20.

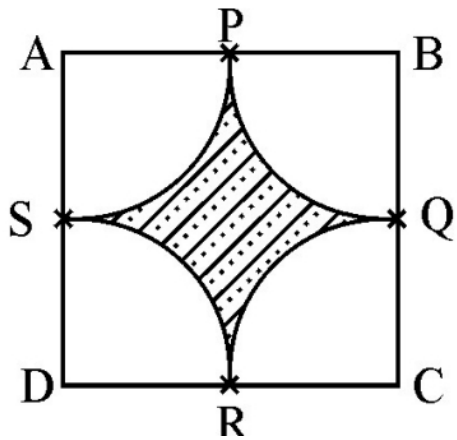

Figure 2: square ABCD

Find the area of the shaded region in fig 2,where areas drawn with centers A,B,C and D intersect in pair at mid-points.P,Q,R and S of the sides AB,BC,CD and DA respectively of a square ABCD of side $12cm$.$[use \pi = 3.14]$

21.

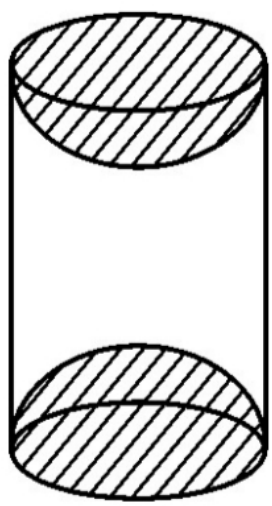

Figure 3: cylinder

A wooden article was made by scooping out a hemisphere from each end of a slid cylinder,as shown in fg 3.if the height of the cylinder is $10cm$ and its base is of eadius $3.5cm$.find the total surface area of the article.

22. The table below shows the salaries of 280 persons

(Salary in thousand₹)	No of persons
$5-10$	49
$10-15$	133
$15-20$	63
$20-25$	15
$25-30$	6
$30-35$	7
$35-40$	4
$40-45$	2
$45-50$	1

Calculate the median salary of the data.

23. A motor boat whose speed is $18km/hr$ in still water takes $1hr$ more to go $24km$ upstream than to return down stream to the same spot.Find the speed of the stream.
(OR)
A train travels at a certain average speed for a distance if $63km$ and then travels at a distance of $72km$ at an average speed of $6km/hr$ more than its original speed.If it takes $3hours$ to complete total journey,what is the original average speed?

24. The sum of four consecutive numbers in an AP is the ratio of the product of the first andthe last term to the product of two middle terms is $7:5$.Find the numbers.

25. In an equilateral ΔABC ,D is a point on side BC such that BD=$\frac{1}{3}$BC prove that $9(AD)^2 = 7(AB)^2$.
(OR)
Prove that in a right triangle,the square on the hypotenuse is equal to the sum of the square on the other sides.

26. Draw a triangle ABC with $BC = 6cm$,$AB = 5cm$ and $\angle = 60°$.Then constuct a triangle whose sides are $\frac{3}{4}$ of the corresponding sides of the ΔABC.

27. Prove that $\frac{\sin A - 2\sin^3 A}{2\cos^3 A - \cos A} = \tan A$

28. The diameters of the lower and upper ends of a bucket in the form of a frustum of a cone are $10cm$ and $30cm$ respectively.If its height is $24cm$,find:
    i) The area of the meta sheet used to make the bucket.
    ii) Why we should avoid the bucket made by ordinary plastic? [$use\pi = 3.14$]

29. As observed from the top of a $100m$ high light house from the sea-level,the angles of depression of two ships are $30°$ and $45°$.If one ship is exactly behind the other on the same side of the light house,find the distance between the two ships.[$use\sqrt{3} = 1.732$]

30. The mean of the following distribution is 18.Find the frequency f of the c lass $19 - 21$.

class	11-13	13-15	15-17	17-19	19-21	21-23	23-25
frequency	3	6	9	13	f	5	4

(OR) The following distribution gives the daily income of 50 workers of a factory:

DailyIncome(in₹)	100-120	120-140	140-160	160-180	180-200	
Number of workers	12	14	8	6	10	

Convert the distrubution above to a less than type cumulative frequency distribution and draw its ogive.