# Copyright Notice

These slides are distributed under the Creative Commons License.

DeepLearning.ai makes these slides available for educational purposes. You may not use or distribute these slides for commercial purposes. You may make copies of these slides and use or distribute them for educational purposes as long as you cite DeepLearning.AI as the source of the slides.

For the rest of the details of the license, see https://creativecommons.org/licenses/by-sa/2.0/legalcode

DeepLearning.AI

# Math for Machine Learning

## Linear algebra - Week 1

DeepLearning.AI

# System of Linear Equations

## Linear Algebra Applied I

# Machine Learning

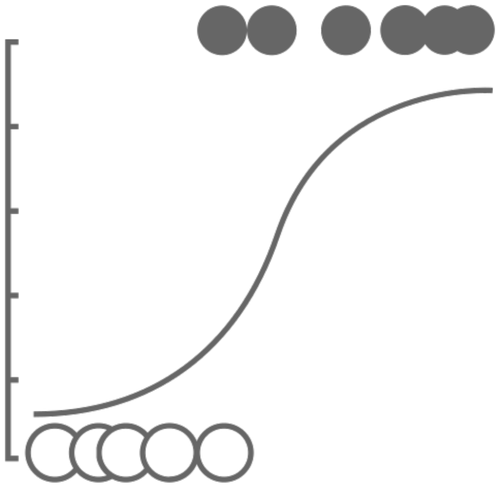

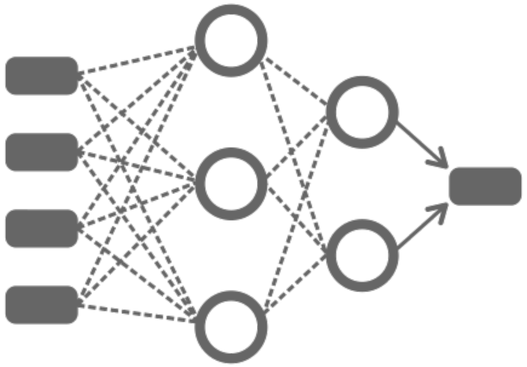

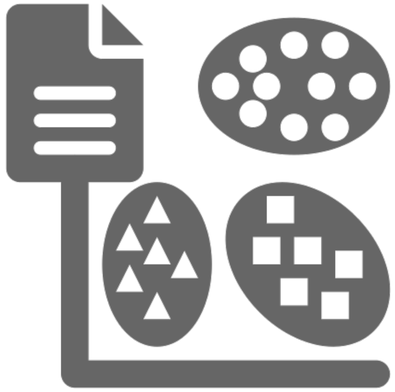

# Machine Learning

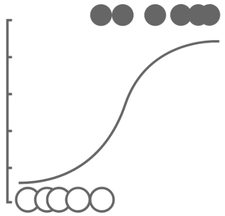

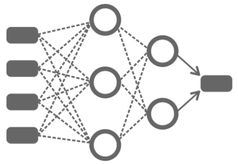

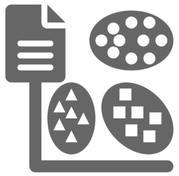

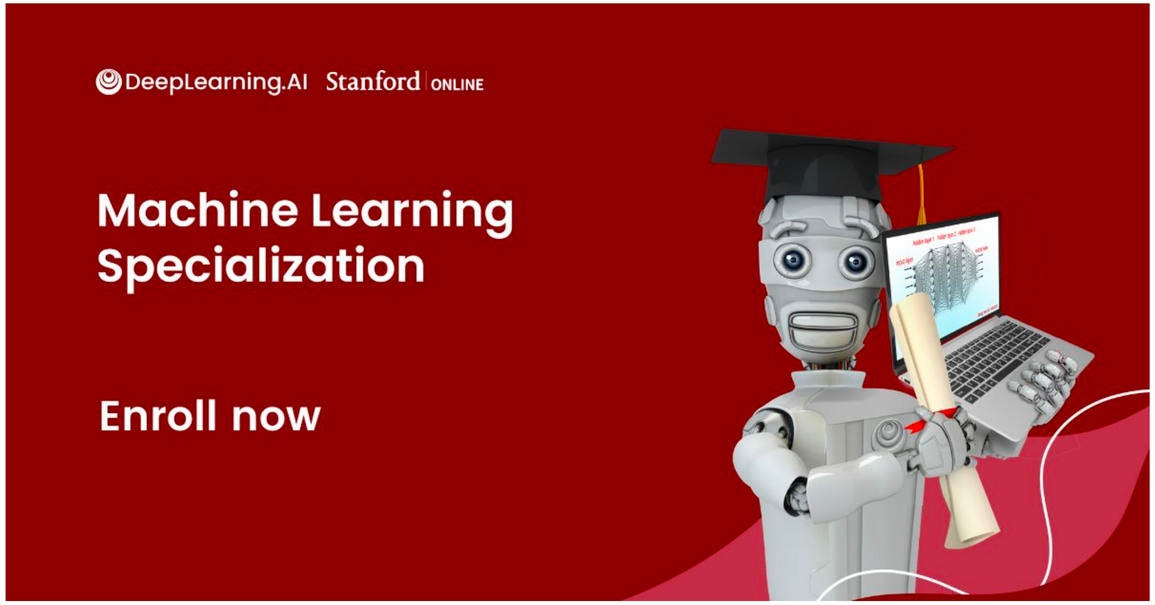


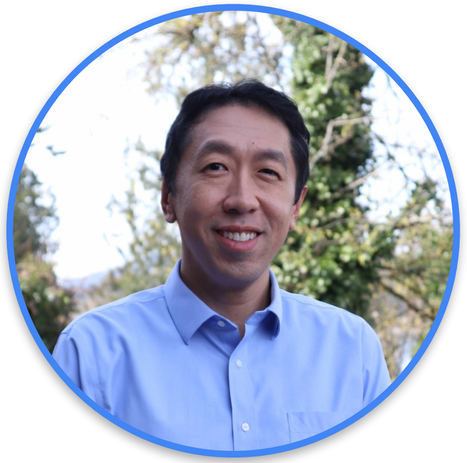

Don't worry about the math!

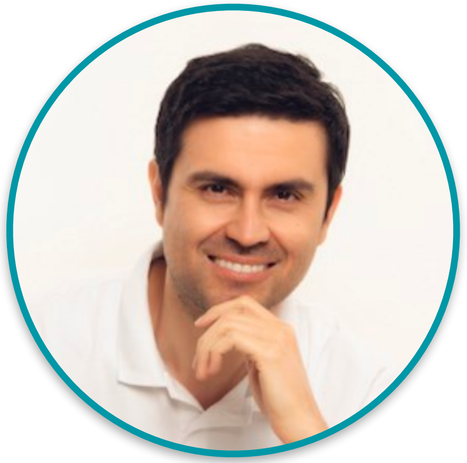

Don't worry about the machine learning!

# Linear Algebra and Machine Learning

## Linear Regression

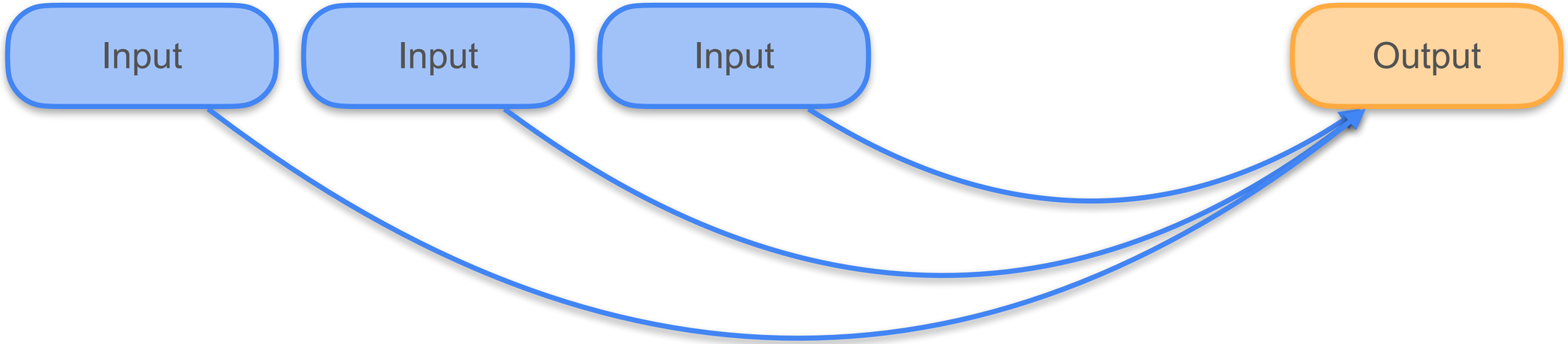

*Supervised Machine Learning*

# Linear Algebra and Machine Learning

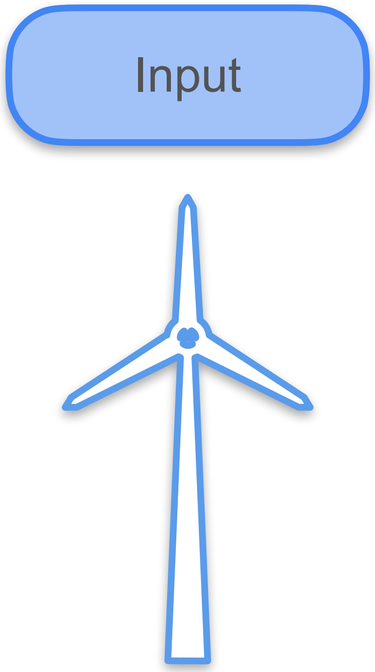


wind speed

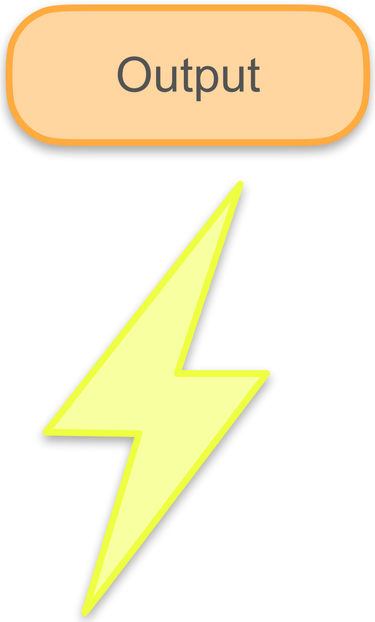


power output

# Linear Algebra and Machine Learning

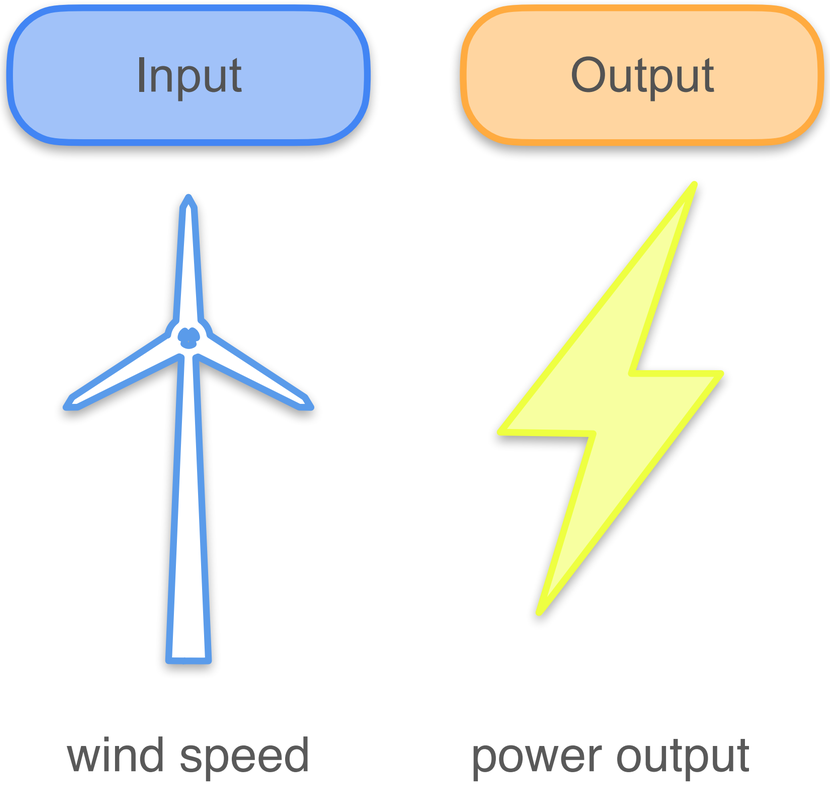


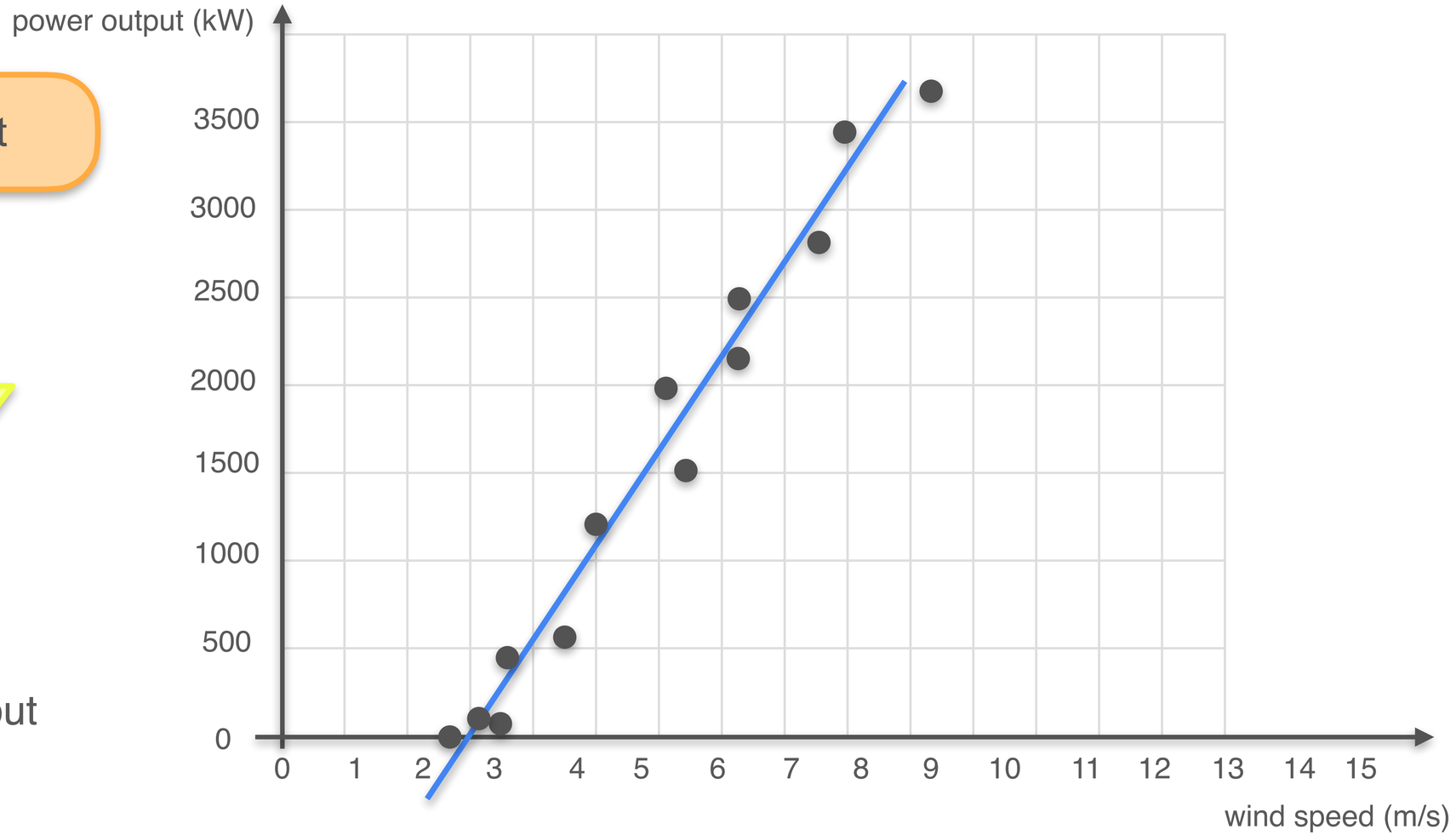

# Linear Algebra and Machine Learning

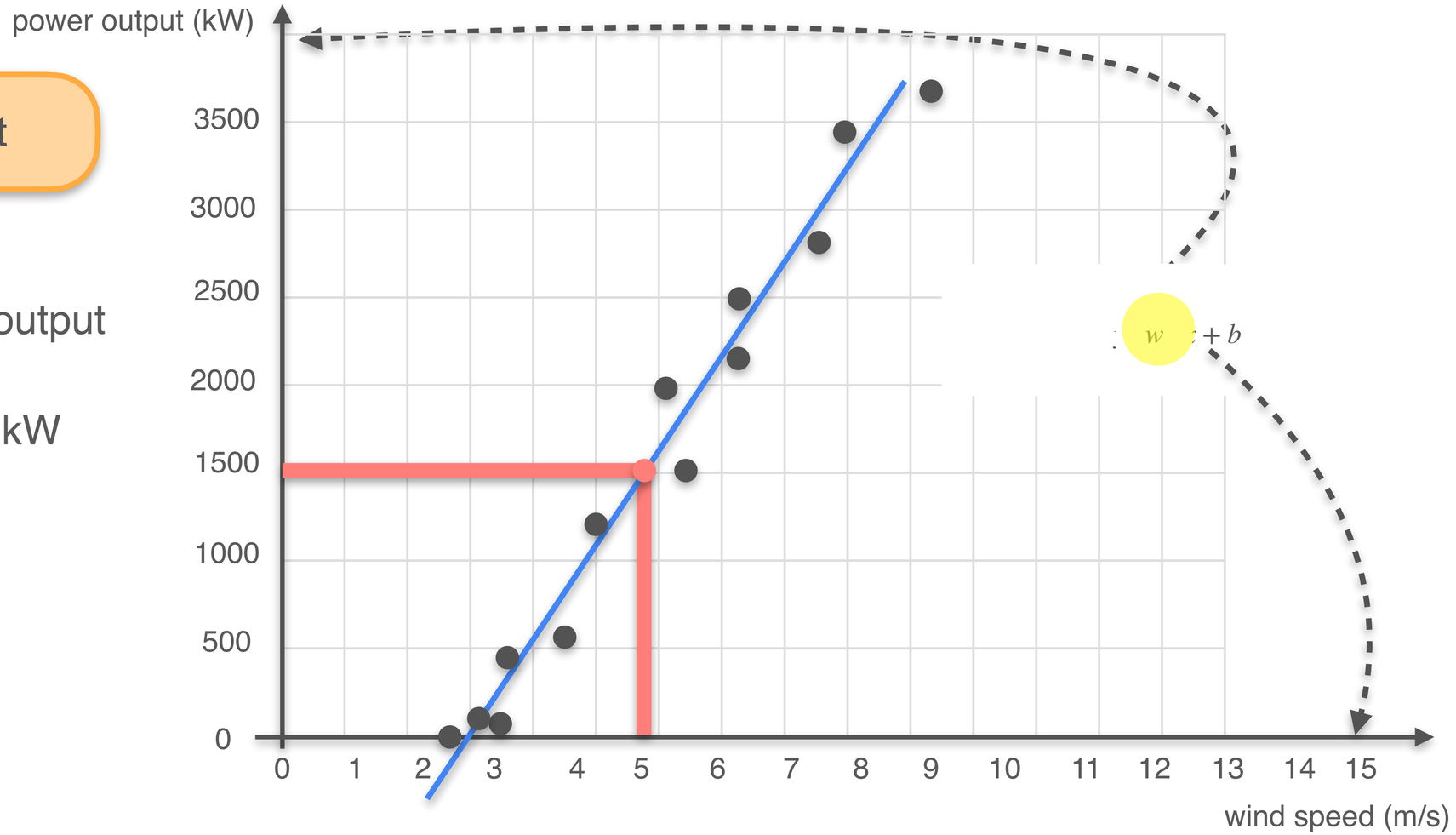

Input

Output

$m \times$ wind speed $+ b$ $=$ power output

5m/s

1500kW

# Linear Algebra and Machine Learning

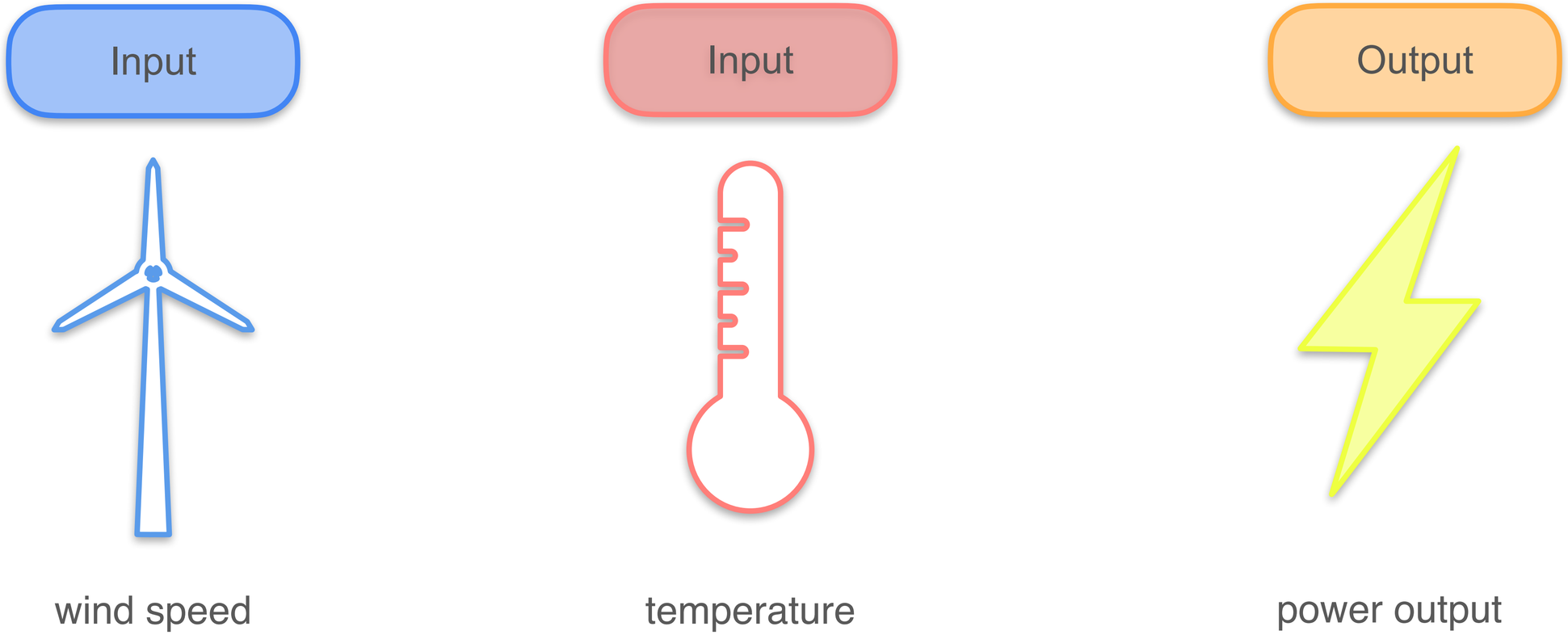

# Linear Algebra and Machine Learning

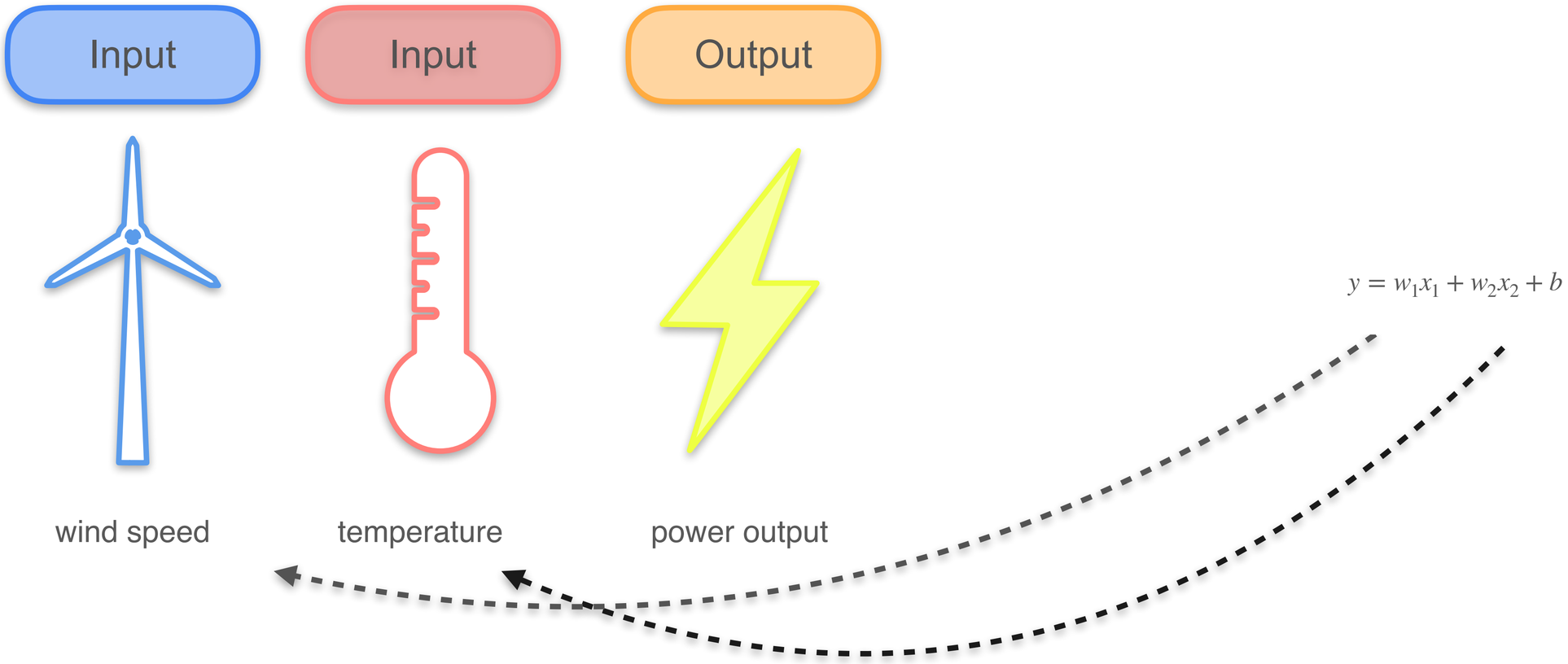

# Linear Algebra and Machine Learning

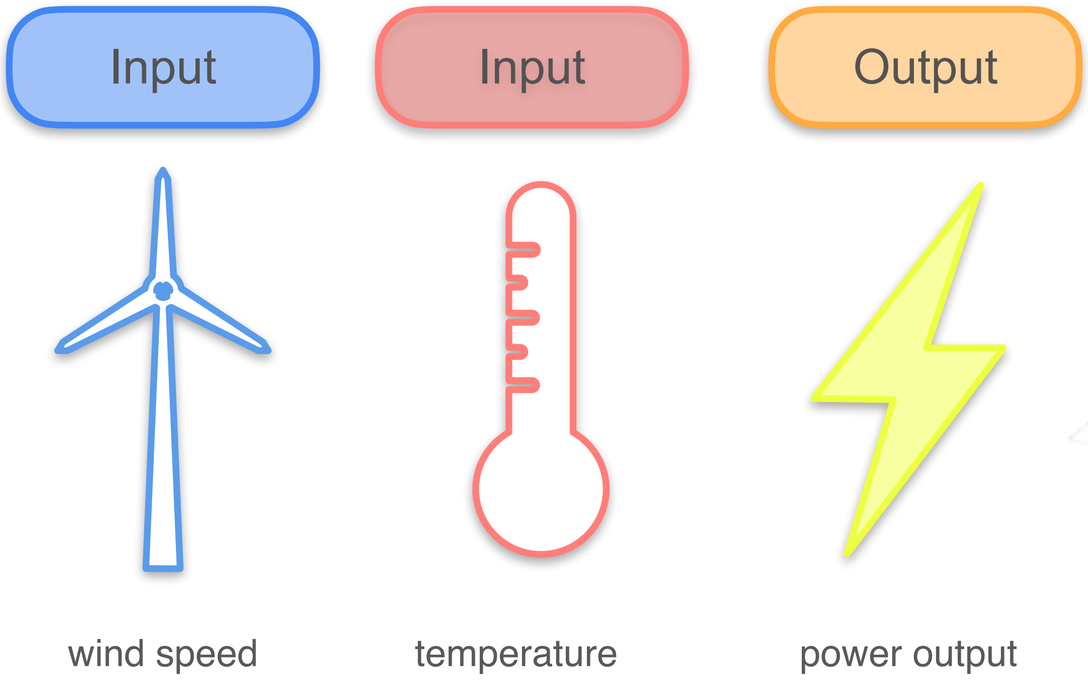


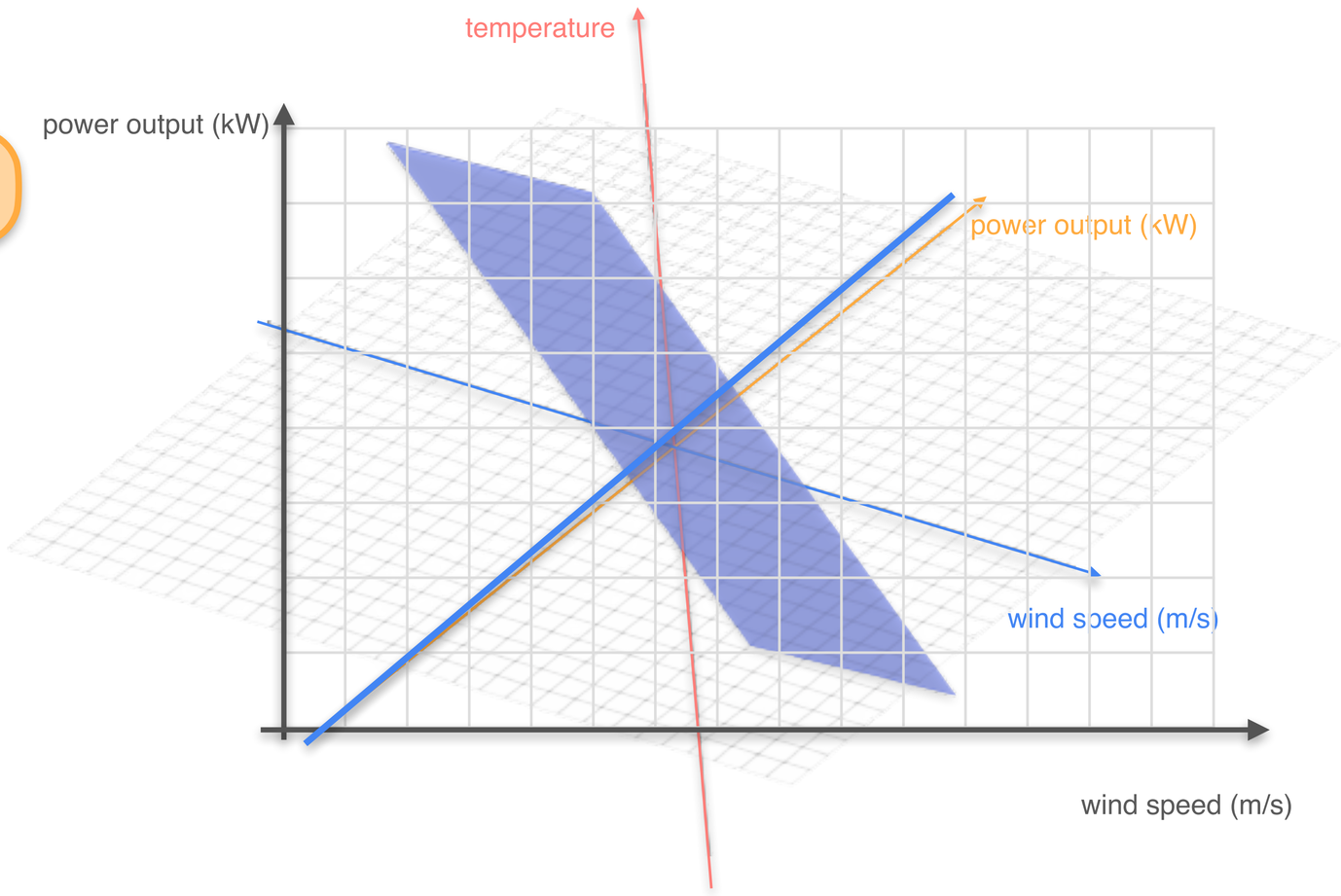

# Linear Algebra and Machine Learning

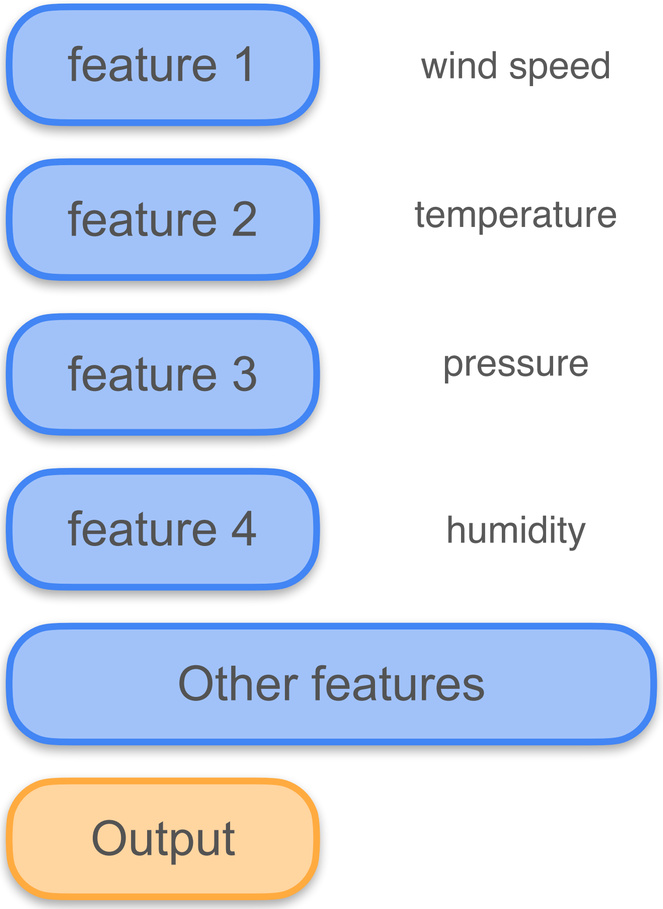

# Linear Algebra and Machine Learning

$w_1$ feature 1 $+$ $w_2$ feature 2 $+$ $w_3$ feature 3 $+$ $w_4$ feature 4 $+$ $b$ $=$ Output

TARGET

# Linear Algebra and Machine Learning

$$w_1 x_1 + w_2 x_2 + \cdots + w_n x_n + b = y$$

TARGET

# Linear Algebra and Machine Learning

$$w_1 \; x_1^{(1)} + w_2 \; x_2^{(1)} + \cdots + w_n \; x_n^{(1)} + b = y^{(1)}$$

$$w_1 \; x_1^{(2)} + w_2 \; x_2^{(2)} + \cdots + w_n \; x_n^{(2)} + b = y^{(2)}$$

$$w_1 \; x_1^{(3)} + w_2 \; x_2^{(3)} + \cdots + w_n \; x_n^{(3)} + b = y^{(3)}$$

**System of Linear Equations**

$$\vdots$$

$$w_1 \; x_1^{(m)} + w_2 \; x_2^{(m)} + \cdots + w_n \; x_n^{(m)} + b = y^{(m)}$$

DeepLearning.AI

# System of Linear Equations

## Linear Algebra Applied II

# Linear Algebra and Machine Learning

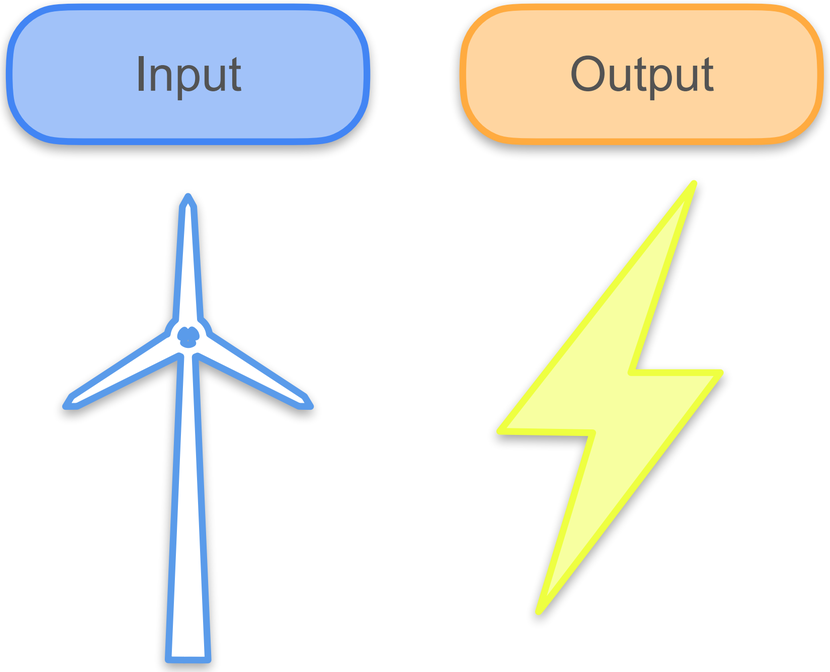


wind speed  electrical power output

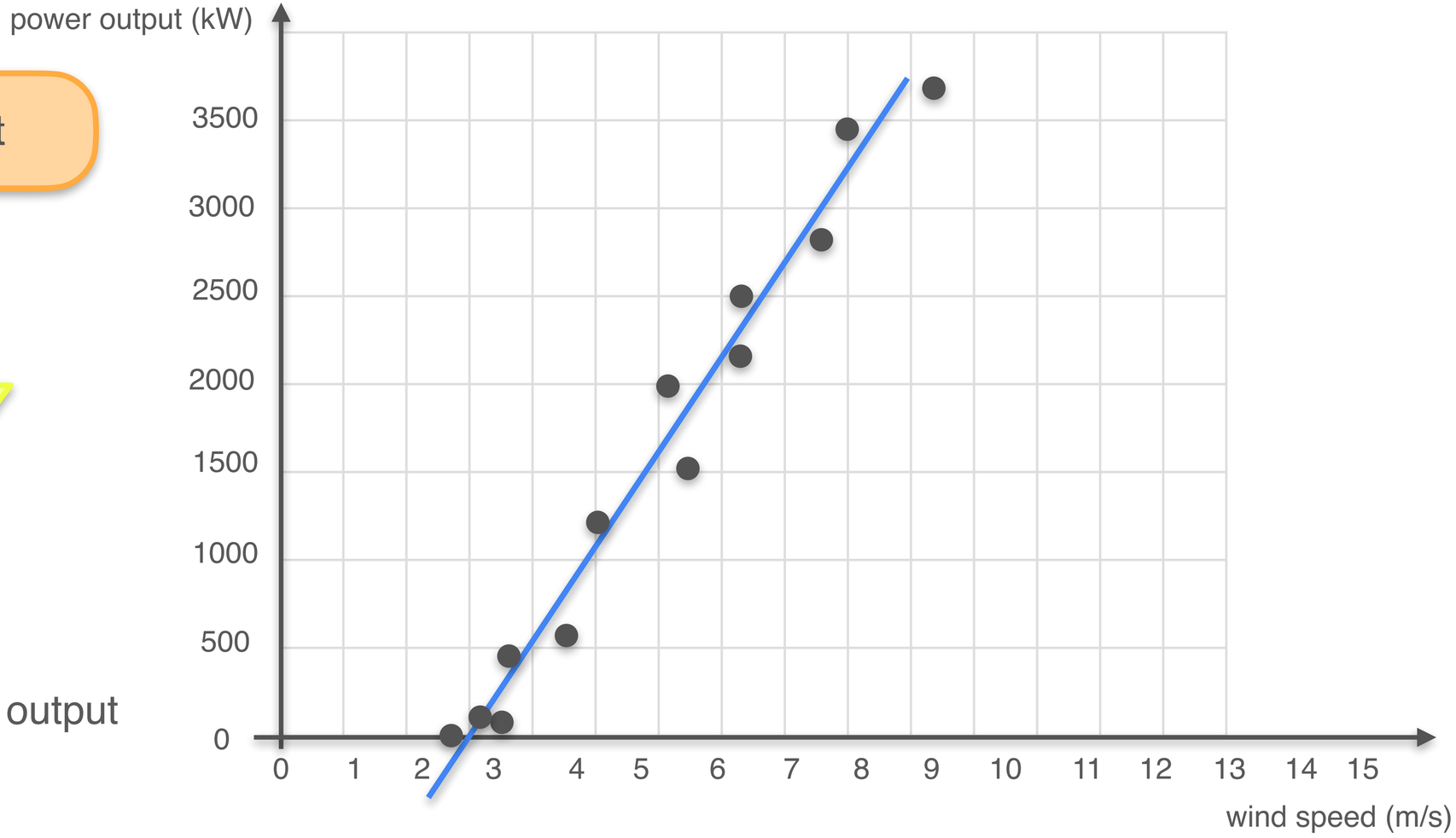

# Linear Algebra and Machine Learning

| wind speed | temperatur | pressure | humidity | ... | feature n | target |
|---|---|---|---|---|---|---|
| $x_1$ | $x_2$ | $x_3$ | $x_4$ | | $x_n$ | |

# Linear Algebra and Machine Learning

| wind speed | | temperatur | | pressure | | humidity | | ... | | feature n | | | | target |
|---|---|---|---|---|---|---|---|---|---|---|---|---|---|---|
| $w_1 x_1^{(1)}$ | + | $w_2 x_2^{(1)}$ | + | $w_3 x_3^{(1)}$ | + | $w_4 x_4^{(1)}$ | + … + | | | $w_n x_n^{(1)}$ | + | $b$ | = | $y^{(1)}$ |
| $w_1 x_1^{(2)}$ | + | $w_2 x_2^{(2)}$ | + | $w_3 x_3^{(2)}$ | + | $w_4 x_4^{(2)}$ | + … + | | | $w_n x_n^{(2)}$ | + | $b$ | = | $y^{(2)}$ |
| | | | | | | $\vdots$ | | | | | | | | |
| $w_1 x_1^{(m)}$ | + | $w_2 x_2^{(m)}$ | + | $w_3 x_3^{(m)}$ | + | $w_4 x_4^{(m)}$ | + … + | | | $w_n x_n^{(m)}$ | + | $b$ | = | $y^{(m)}$ |

# Linear Algebra and Machine Learning

| wind speed | | temperatur | | pressure | | humidity | | ... | | feature n | | | | target |
|---|---|---|---|---|---|---|---|---|---|---|---|---|---|---|
| $w_1 x_1^{(1)}$ | + | $w_2 x_2^{(1)}$ | + | $w_3 x_3^{(1)}$ | + | $w_4 x_4^{(1)}$ | + … + | | | $w_n x_n^{(1)}$ | + | $b$ | = | $y^{(1)}$ |
| $w_1 x_1^{(2)}$ | + | $w_2 x_2^{(2)}$ | + | $w_3 x_3^{(2)}$ | + | $w_4 x_4^{(2)}$ | + … + | | | $w_n x_n^{(2)}$ | + | $b$ | = | $y^{(2)}$ |
| | | | | | ⋮ | | | | | | | | | |
| $w_1 x_1^{(m)}$ | + | $w_2 x_2^{(m)}$ | + | $w_3 x_3^{(m)}$ | + | $w_4 x_4^{(m)}$ | + … + | | | $w_n x_n^{(m)}$ | + | $b$ | = | $y^{(m)}$ |

# Linear Algebra and Machine Learning

$$w \cdot X + b = Y$$

$$\begin{bmatrix} w_1 & w_2 & w_3 & w_4 & \dots & w_n \end{bmatrix}$$

**vector**

$$\begin{bmatrix} x_1^{(1)} & x_2^{(1)} & x_3^{(1)} & x_4^{(1)} & \dots & x_n^{(1)} \\ x_1^{(2)} & x_2^{(2)} & x_3^{(2)} & x_4^{(2)} & \dots & x_n^{(2)} \\ & & & \vdots & & \\ x_1^{(m)} & x_2^{(m)} & x_3^{(m)} & x_4^{(m)} & \dots & x_n^{(m)} \end{bmatrix}$$

**matrix**

$$\begin{bmatrix} y^{(1)} & y^{(2)} & \dots & y^{(m)} \end{bmatrix}$$

**vector**

# Linear Algebra and Machine Learning

| wind speed | temperatur | pressure | humidity | ... | feature n | | | target |
|---|---|---|---|---|---|---|---|---|
| $w_1 x_1^{(1)}$ | $+ \; w_2 x_2^{(1)}$ | $+ \; w_3 x_3^{(1)}$ | $+ \; w_4 x_4^{(1)}$ | $+ \dots +$ | $w_n x_n^{(1)}$ | $+ \; b$ | $=$ | $y^{(1)}$ |
| $w_1 x_1^{(2)}$ | $+ \; w_2 x_2^{(2)}$ | $+ \; w_3 x_3^{(2)}$ | $+ \; w_4 x_4^{(2)}$ | $+ \dots +$ | $w_n x_n^{(2)}$ | $+ \; b$ | $=$ | $y^{(2)}$ |
| | | | $\vdots$ | | | | | |
| $w_1 x_1^{(m)}$ | $+ \; w_2 x_2^{(m)}$ | $+ \; w_3 x_3^{(m)}$ | $+ \; w_4 x_4^{(m)}$ | $+ \dots +$ | $w_n x_n^{(m)}$ | $+ \; b$ | $=$ | $y^{(m)}$ |

**System of Linear Equations**

# Plan for the Week

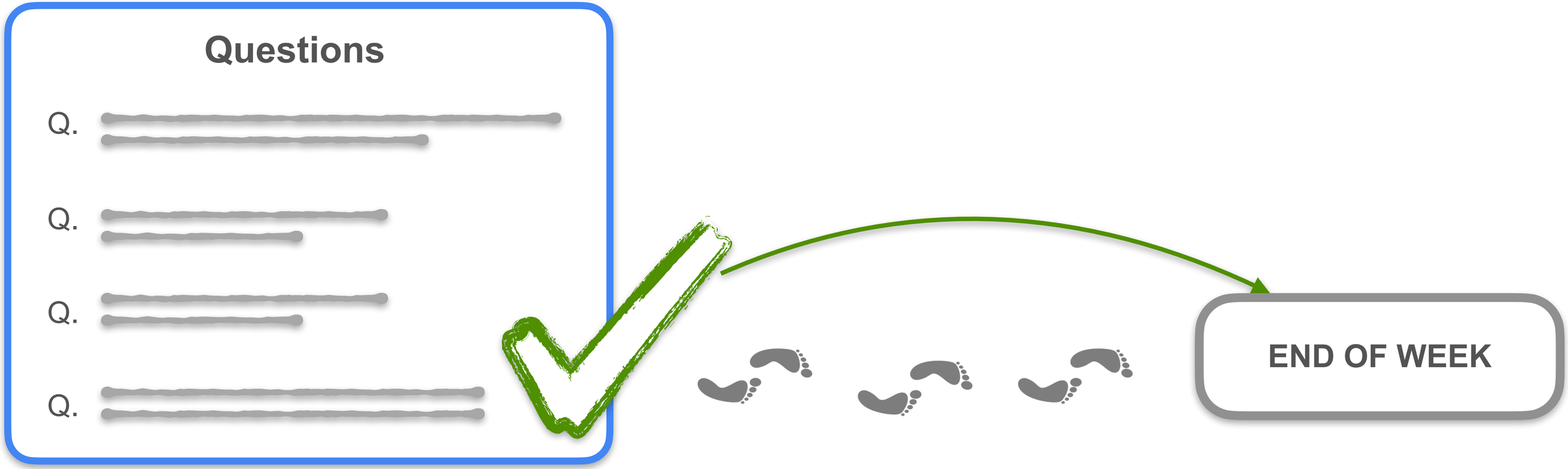

Common vector and matrix operations

# Plan for the Week

Systems of Linear Equations

Representing systems as vectors and matrices

Computing the determinant of matrices

# Check your Knowledge

| | |
|---|---|
| Linear Algebra | Your algebra score added to your calculus score minus your probability score was 6 |
| Calculus | Your algebra score minus your calculus score plus double your probability score was 4. |
| Probability & Statistics | Four times your algebra score minus double your calculus score added to your probability score was 10 |

**Represent these statements as a system of linear equations.**

# Check your Knowledge

| | | | |
|---|---|---|---|
| a | Linear Algebra | Your algebra score added to your calculus score minus your probability score was 6 | $a + c - p = 6$ |
| c | Calculus | Your algebra score minus your calculus score plus double your probability score was 4. | $a - c + 2p = 4$ |
| p | Probability & Statistics | Four times your algebra score minus double your calculus score added to your probability score was 10 | $4a - 2c + p = 10$ |

**Represent these statements as a system of linear equations.**

# Check your Knowledge

$$1a + 1c - 1p = 6$$

What are the weights, w? a, c, p

What are the features, x?

$$1a - 1c + 2p = 4$$

The targets, y? 6, 4, 10

$$4a - 2c + 1p = 10$$

# Check your Knowledge

Is this system singular or non-singular?

Can you solve this system of equations?

Can you represent this system as a matrix and a vector?

Can you calculate the determinant of that matrix?

$$a + c - p = 6$$

$$a - c + 2p = 4$$

$$4a - 2c + p = 10$$

# What to expect

You're here

1. System of sentences
2. System of linear equations
3. Visualising systems of linear equations
4. Singular and Non-Singular matrices
5. Determinant of matrices

DeepLearning.AI

# System of Linear Equations

## System of sentences

# Systems of sentences

**System 1**

The dog is **black**
The cat is **orange**

Complete

**Non-singular**

**System 2**

The dog is **black**
The dog is **black**

Redundant

**Singular**

**System 3**

The dog is **black**
The dog is **white**

Contradictory

**Singular**

# Systems of sentences

**System 1**

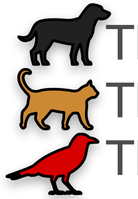

The dog is **black**
The cat is **orange**
The bird is **red**

Complete

**Non-singular**

**System 2**

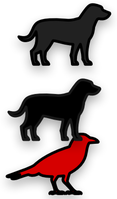

The dog is **black**
The dog is **black**
The bird is **red**

Redundant

**Singular**

**System 3**

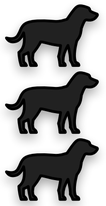

The dog is **black**
The dog is **black**
The dog is **black**

Redundant

**Singular**

**System 4**

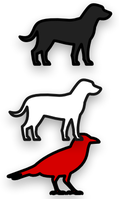

The dog is **black**
The dog is **white**
The bird is **red**

Contradictory

**Singular**

# Quiz: Systems of sentences

Given this system:

- Between the dog, the cat, and the bird, one is red.
- Between the dog and the cat, one is orange.
- The dog is black.

**Problem 1:**

What color is the bird?

**Problem 2:**

Is this system singular or non-singular?

# Solution: Systems of information

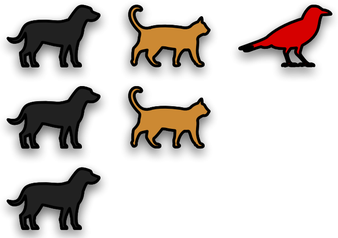

Given this system:

- Between the dog, the cat, and the bird, one is red.
- Between the dog and the cat, one is orange.
- The dog is black.

**Solution 1:**

The bird is red. 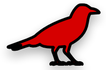

**Solution 2:**

It is non-singular. 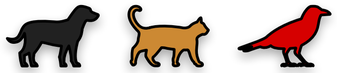

DeepLearning.AI

# System of Linear Equations

## System of equations

# Sentences → Equations

**Sentences**

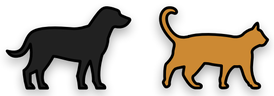

Between the dog and the cat, one is black.

**Sentences with numbers**

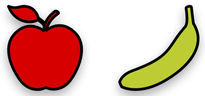

The price of an apple and a banana is $10.

**Equations**

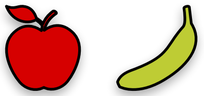

$a + b = 10$

# Quiz: Systems of equations 1

You go two days in a row and collect this information:

- **Day 1:** You bought an apple and a banana and they cost $10.
- **Day 2:** You bought an apple and two bananas and they cost $12.

**Question:** How much does each fruit cost?

# Solution: Systems of equations 1

- **Day 1:** You bought an apple and a banana and they cost $10.

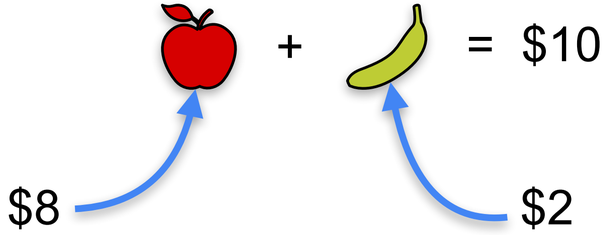


- **Day 2:** You bought an apple and two bananas and they cost $12.

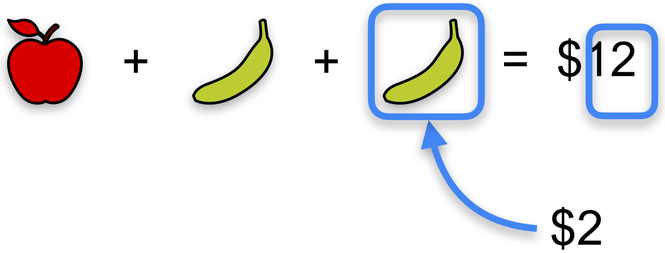


- **Solution:** An apple costs $8, a banana costs $2.

# Quiz: Systems of equations 2

**Problem 1:** You're trying to figure out the price of apples, bananas, and cherries at the store. You go three days in a row, and bring this information.

- **Day 1:** You bought an apple, a banana, and a cherry, and paid $10.
- **Day 2:** You bought an apple, two bananas, and a cherry, and paid $15.
- **Day 3:** You bought an apple, a banana, and two cherries, and paid $12.

How much does each fruit cost?

# Solution: Systems of equations 2

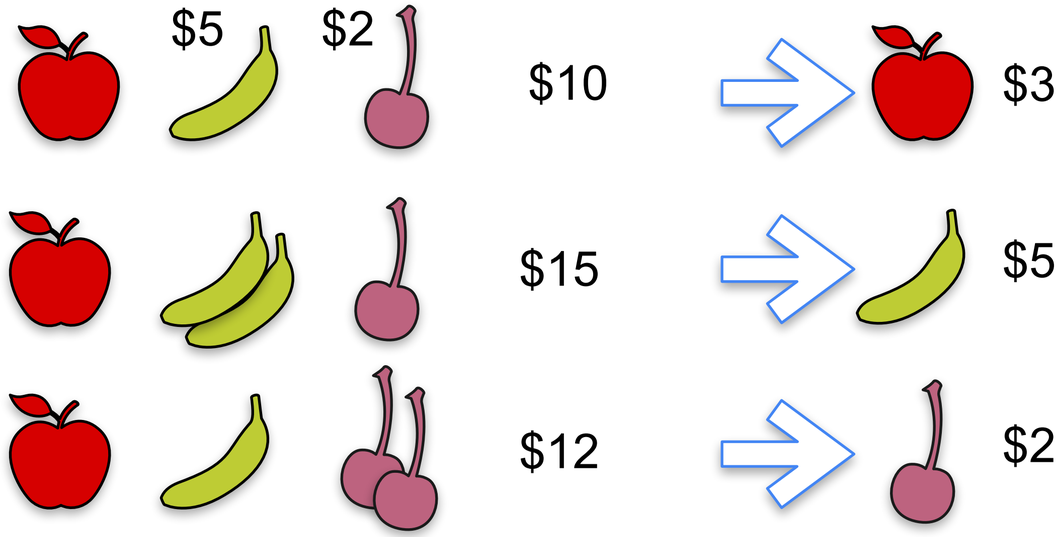


**System of equations 1**

a + b + c = 10
a + 2b + c = 15
a + b + 2c = 12

**Solution**
a = 3
b = 5
c = 2

# Quiz: Systems of equations 3

You go two days in a row and collect this information:

- **Day 1:** You bought an apple and a banana and they cost $10.
- **Day 2:** You bought two apples and two bananas and they cost $20.

**Question:** How much does each fruit cost?

# Solution: Systems of equations 3

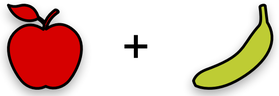

- **Day 1:** You bought an apple and a banana and they cost $10.

+ = $10

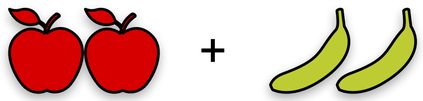

- **Day 2:** You bought two apples and two bananas and they cost $20.

+ = $20

**Same thing!!!**

| | |
|---|---|
| 8 | 2 |
| 5 | 5 |
| 8.3 | 1.7 |
| 0 | 10 |

**Infinitely many solutions!**

# Quiz: Systems of equations 4

You go two days in a row and collect this information:

- **Day 1:** You bought an apple and a banana and they cost $10.
- **Day 2:** You bought two apples and two bananas and they cost $24.

**Question:** How much does each fruit cost?

# Solution: Systems of equations 4

- **Day 1:** You bought an apple and a banana and they cost $10.

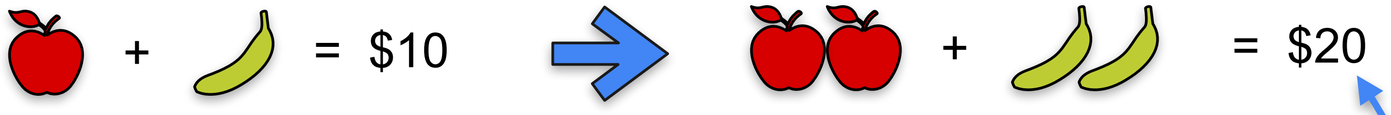


- **Day 2:** You bought two apples and two bananas and they cost $24.

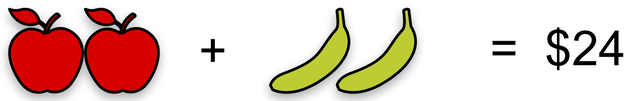


**Contradiction!**

**No solutions!**

# Systems of equations

**System 1**

$a + b = 10$

$a + 2b = 12$

**Unique solution:**

$a = 8$

$b = 2$

**Complete**

**Non-singular**

**System 2**

$a + b = 10$

$2a + 2b = 20$

**Infinite solutions**

$a = 8, 7, 6 \ldots$

$b = 2, 3, 4$

**Redundant**

**Singular**

**System 3**

$a + b = 10$

$2a + 2b = 24$

**No solution**

**Contradictory**

**Singular**

# Quiz: More systems of equations

**System 1**

$a + b + c = 10$
$a + b + 2c = 15$
$a + b + 3c = 20$

**System 2**

$a + b + c = 10$
$a + b + 2c = 15$
$a + b + 3c = 18$

**System 3**

$a + b + c = 10$
$2a + 2b + 2c = 20$
$3a + 3b + 3c = 30$

# Solutions: More systems of equations

**System 2**

$a + b + c = 10$
$a + b + 2c = 15$
$a + b + 3c = 20$

**Infinitely many sols.**

$c = 5$

$a + b = 5$

(0,5,5), (1,4,5), (2,3,5), …

**System 3**

$a + b + c = 10$
$a + b + 2c = 15$
$a + b + 3c = 18$

**No solutions**

From 1st and 2nd:
$c = 5$
From 2nd and 3rd:
$c = 3$

**System 4**

$a + b + c = 10$
$2a + 2b + 2c = 20$
$3a + 3b + 3c = 30$

**Infinitely many solutions**

Any 3 numbers that add to 10 work.
(0,0,10), (2,7,1), …

# What is a linear equation?

## Linear

$a + b = 10$

$2a + 3b = 15$

$3.4a - 48.99b + 2c = 122.5$

Numbers

## Non-linear

$a^2 + b^2 = 10$

$\sin(a) + b^5 = 15$

$2^a - 3^b = 0$

$ab^2 + \frac{b}{a} - \frac{3}{b} - \log(c) = 4^a$

DeepLearning.AI

# System of Linear Equations

## System of equations as lines and planes

# Linear equation → line

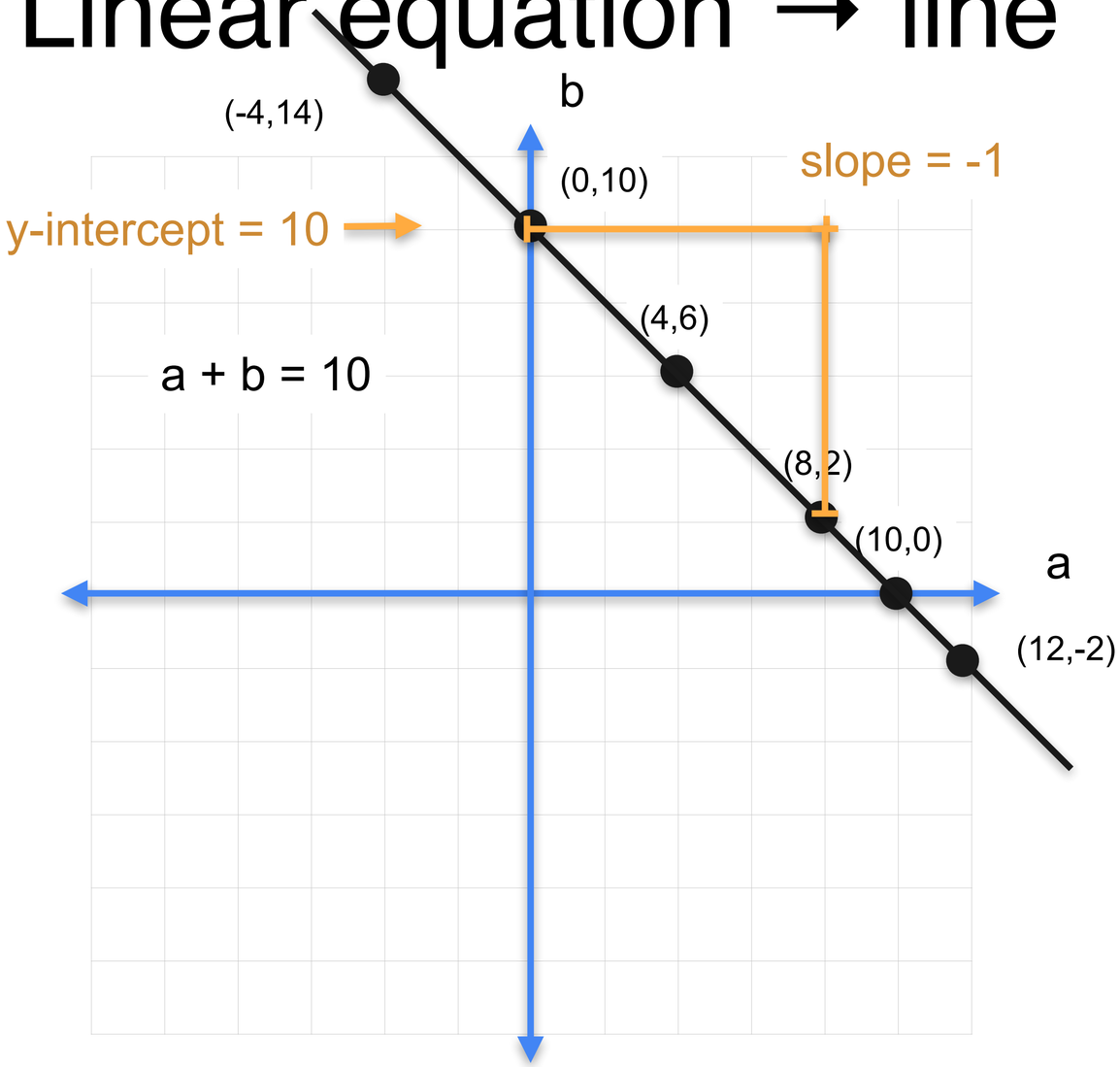


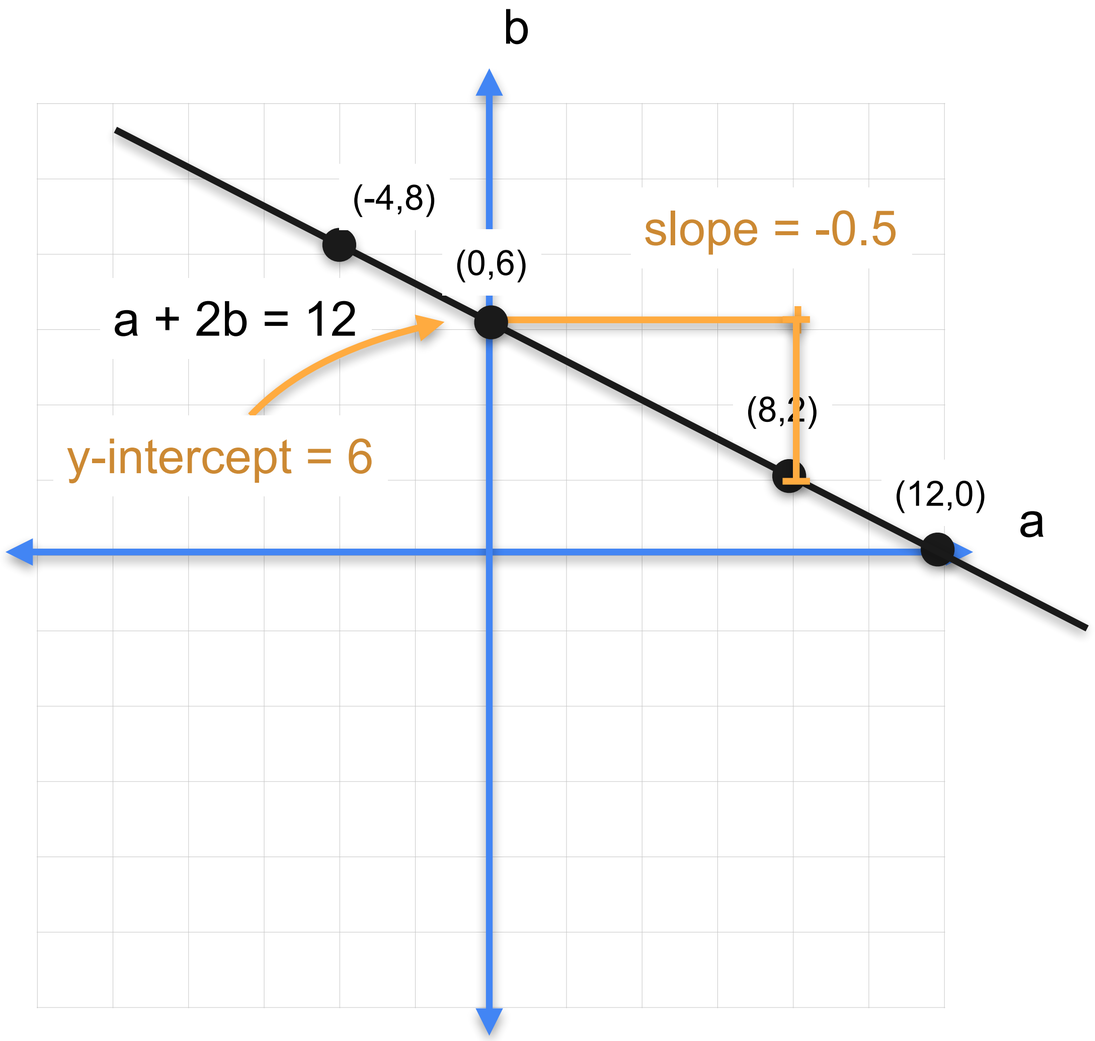

# Linear equation → line

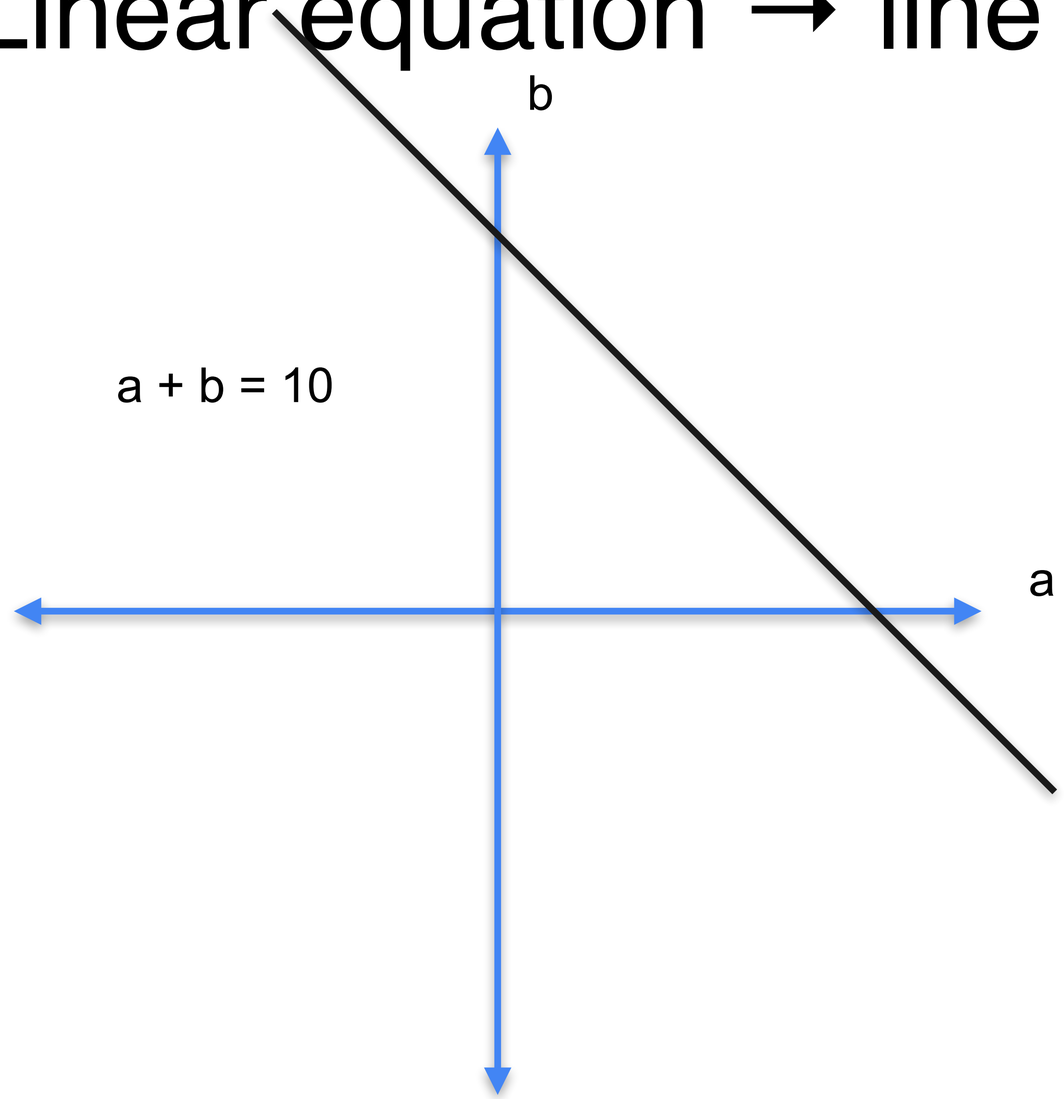


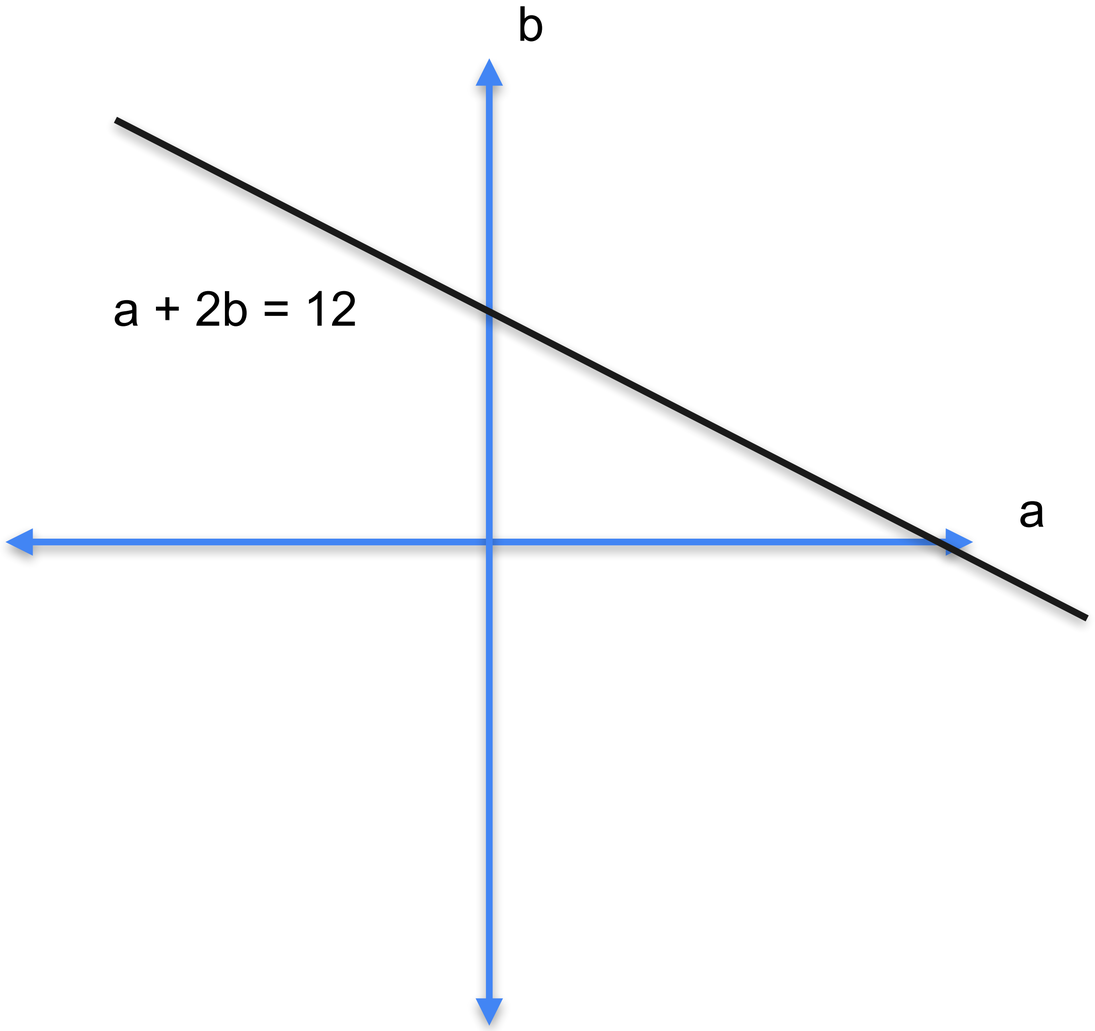

# Linear equation → line

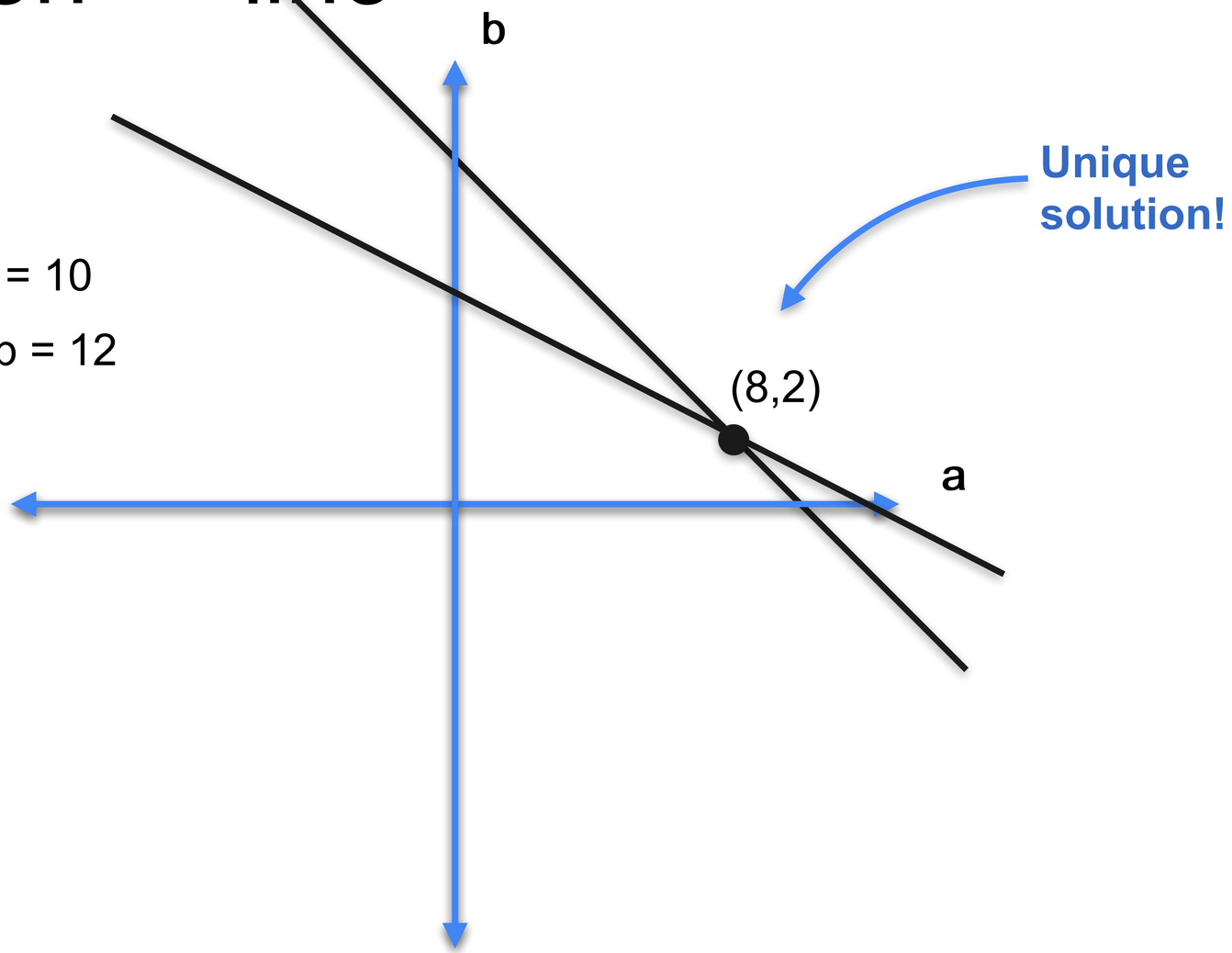

$a + b = 10$

$a + 2b = 12$

# Linear equation → line

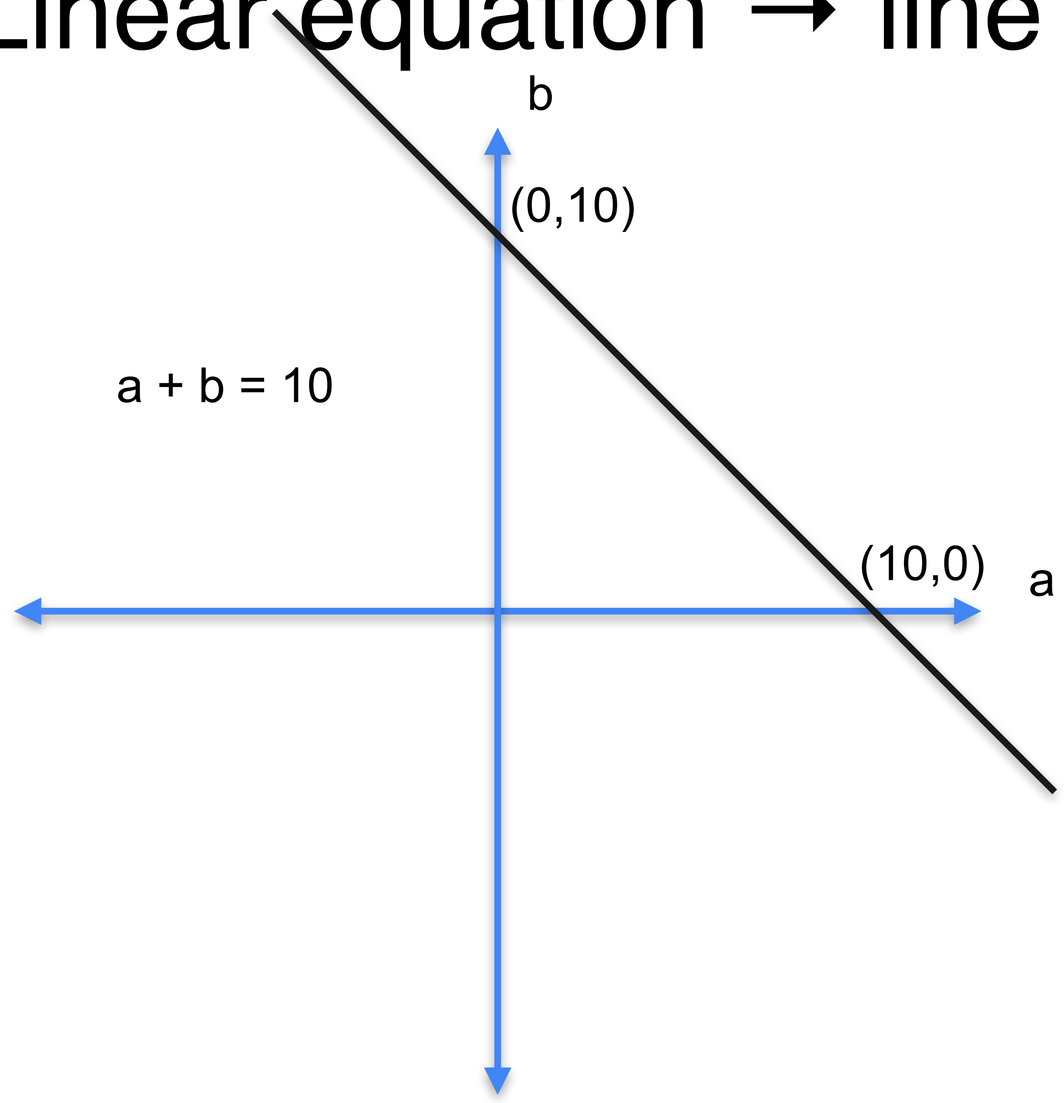


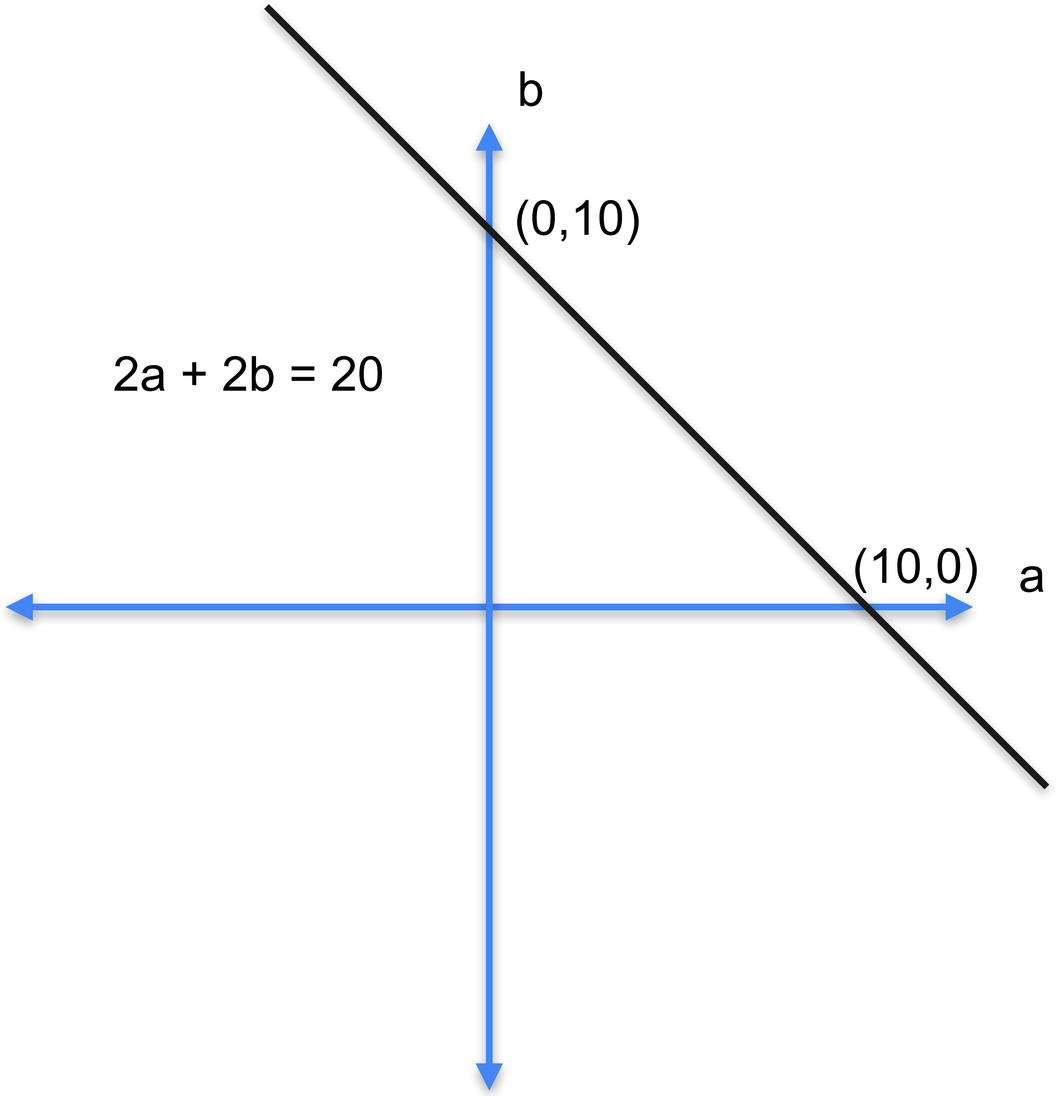

# Linear equation → line

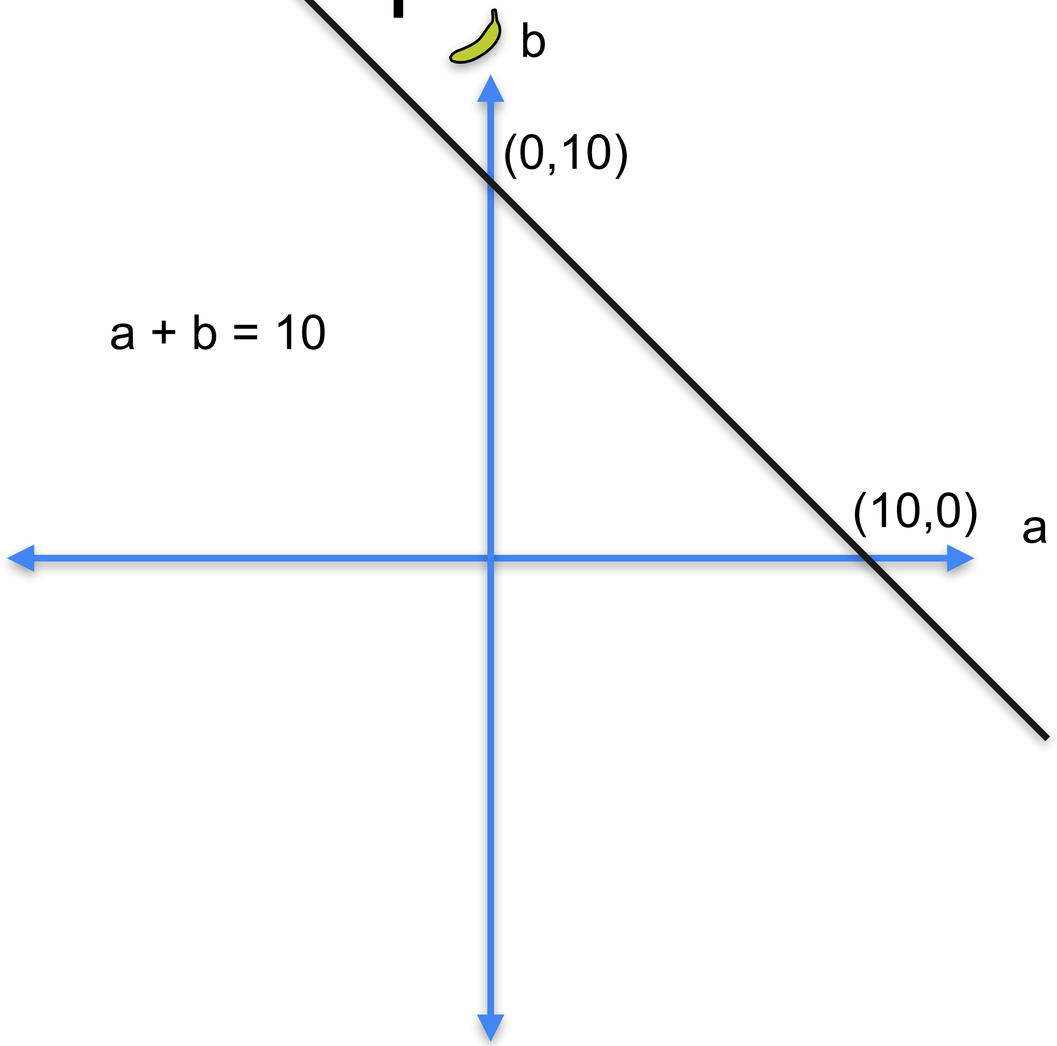


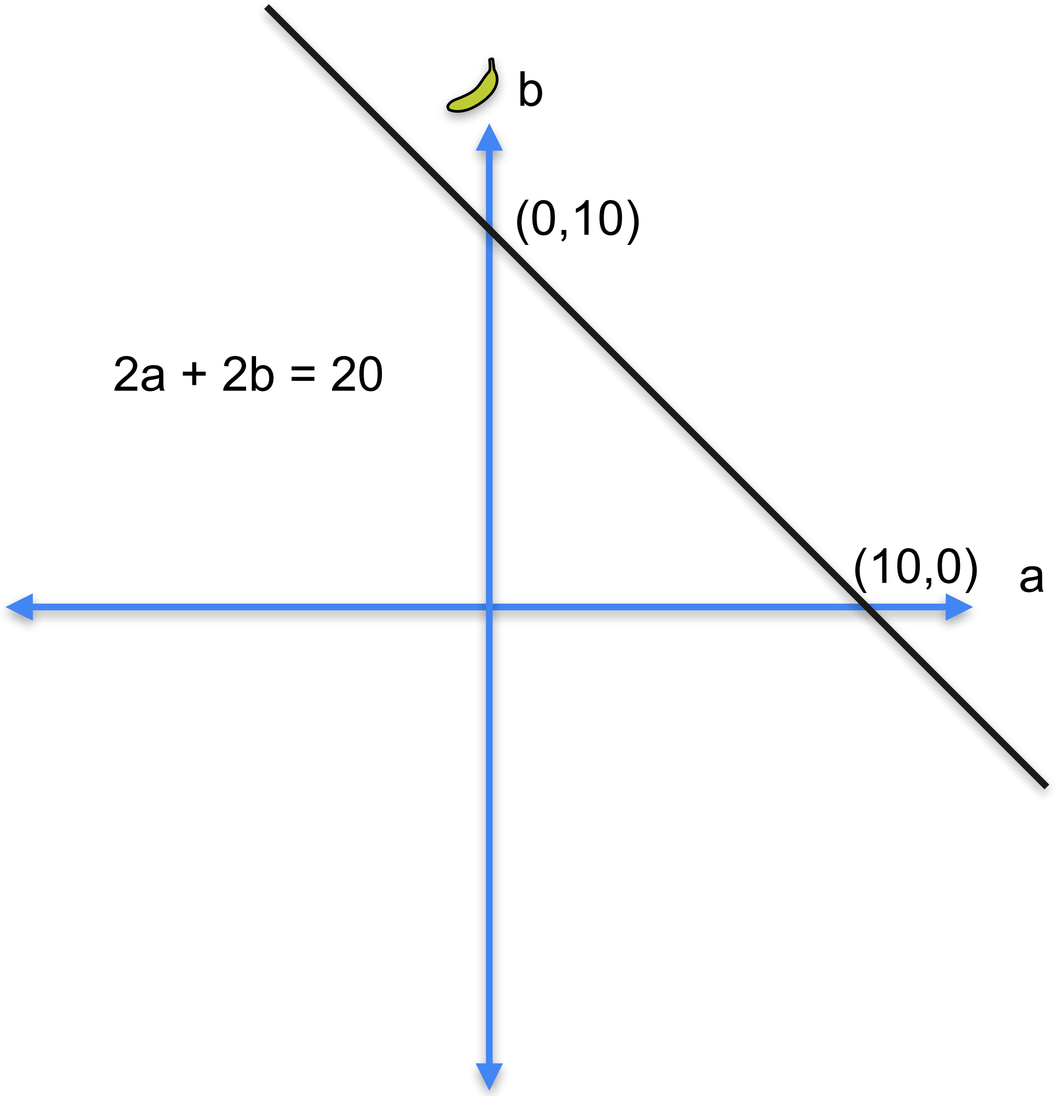

# Linear equation → line

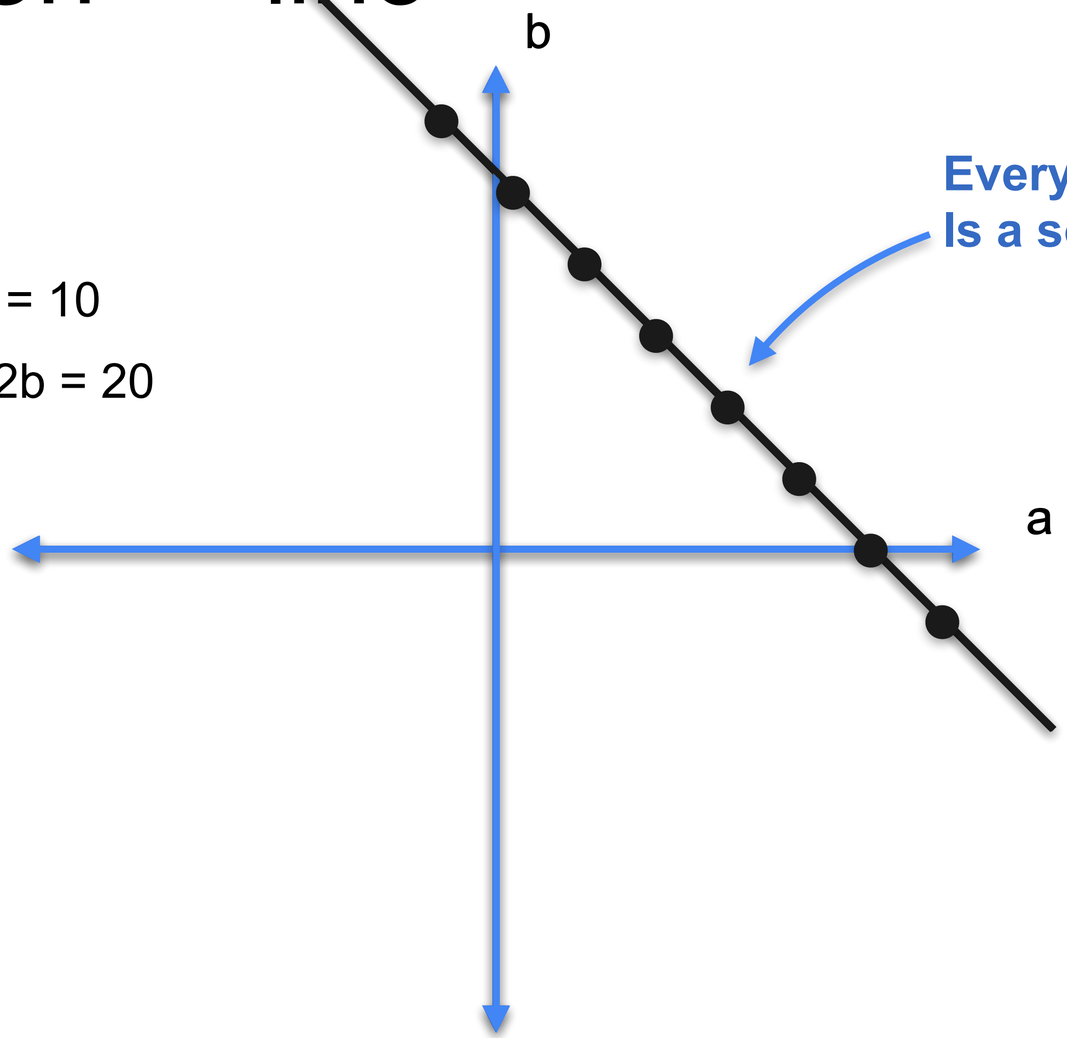

$a + b = 10$

$2a + 2b = 20$

**Every point in the line Is a solution!**

# Linear equation → line

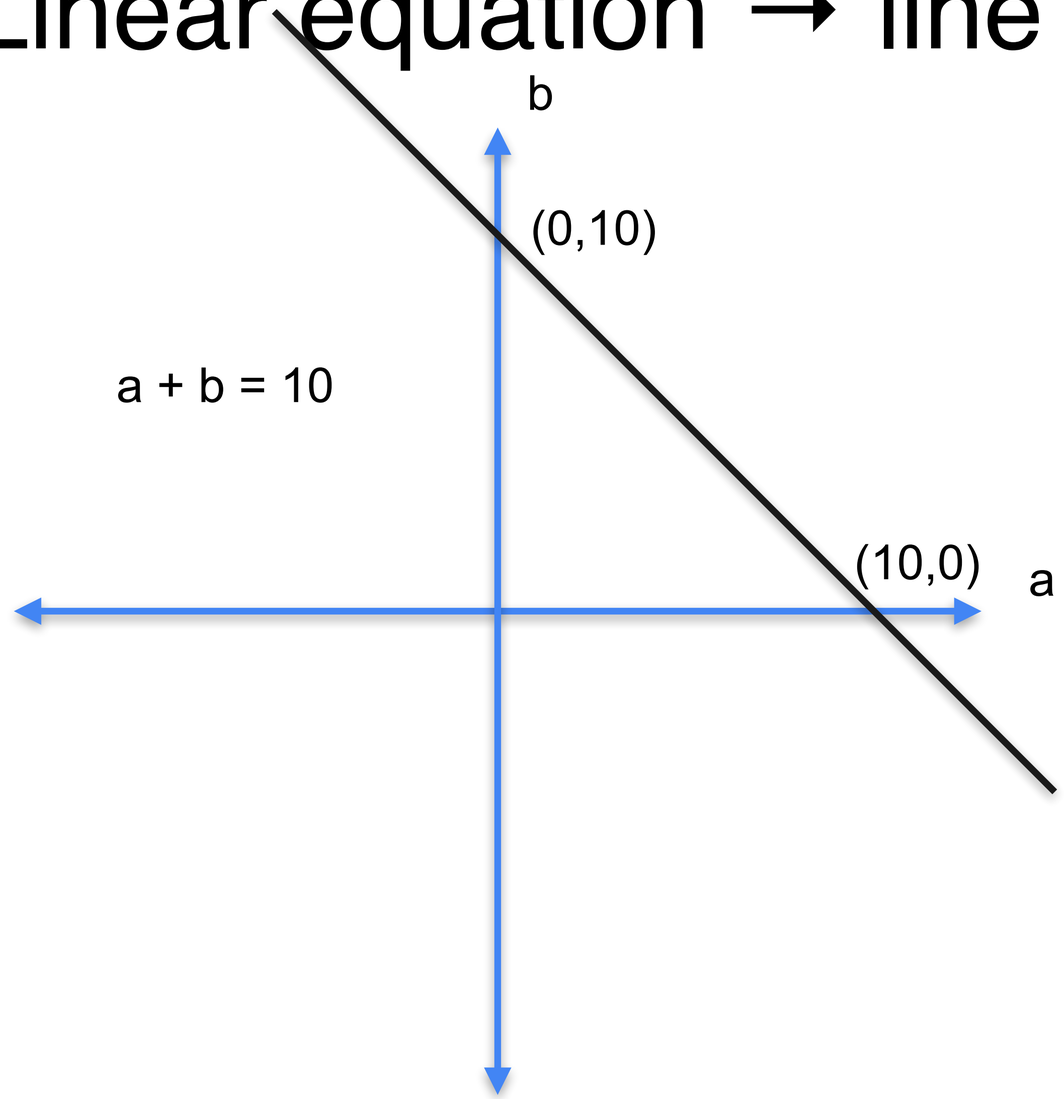


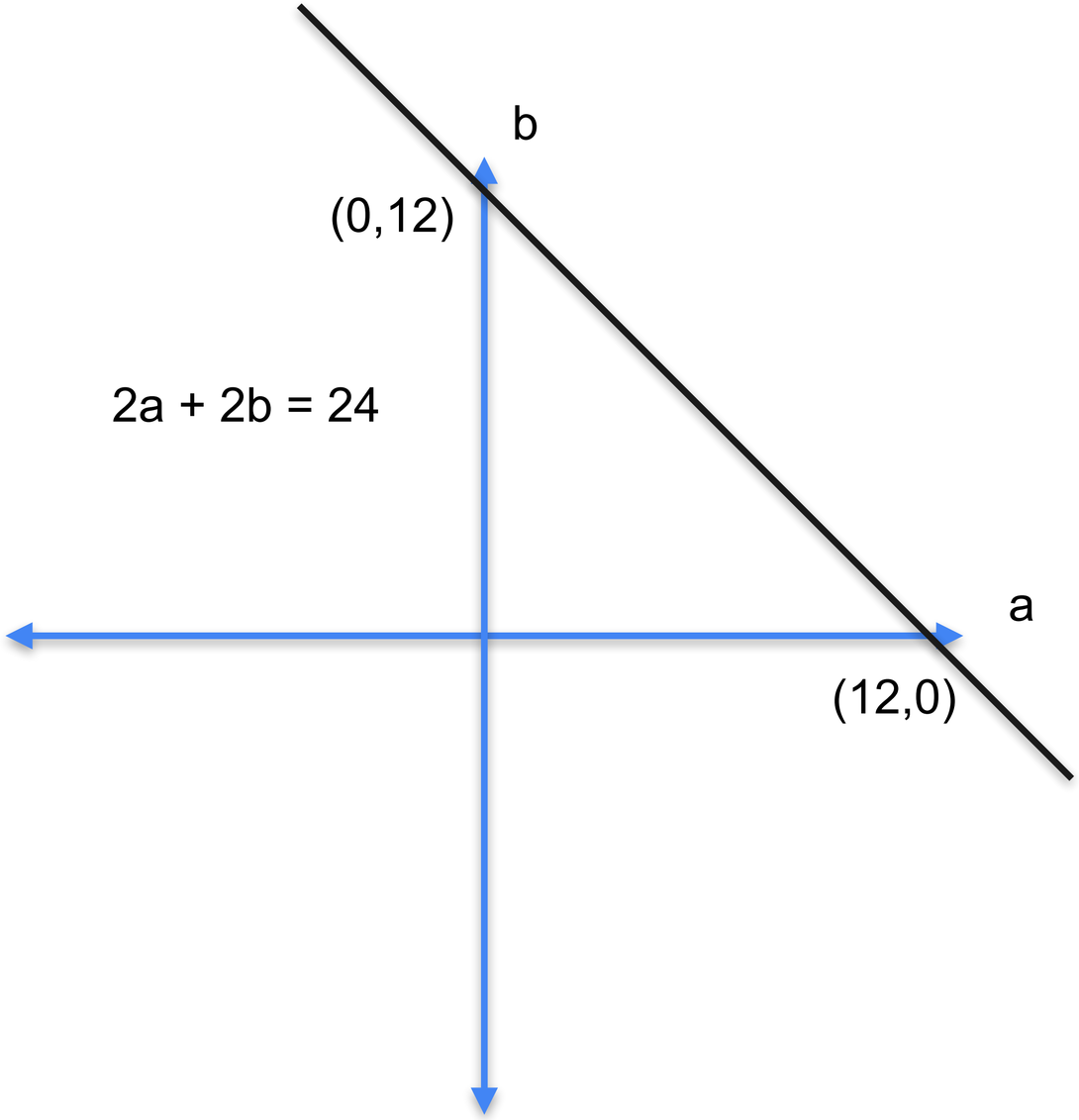

# Linear equation → line

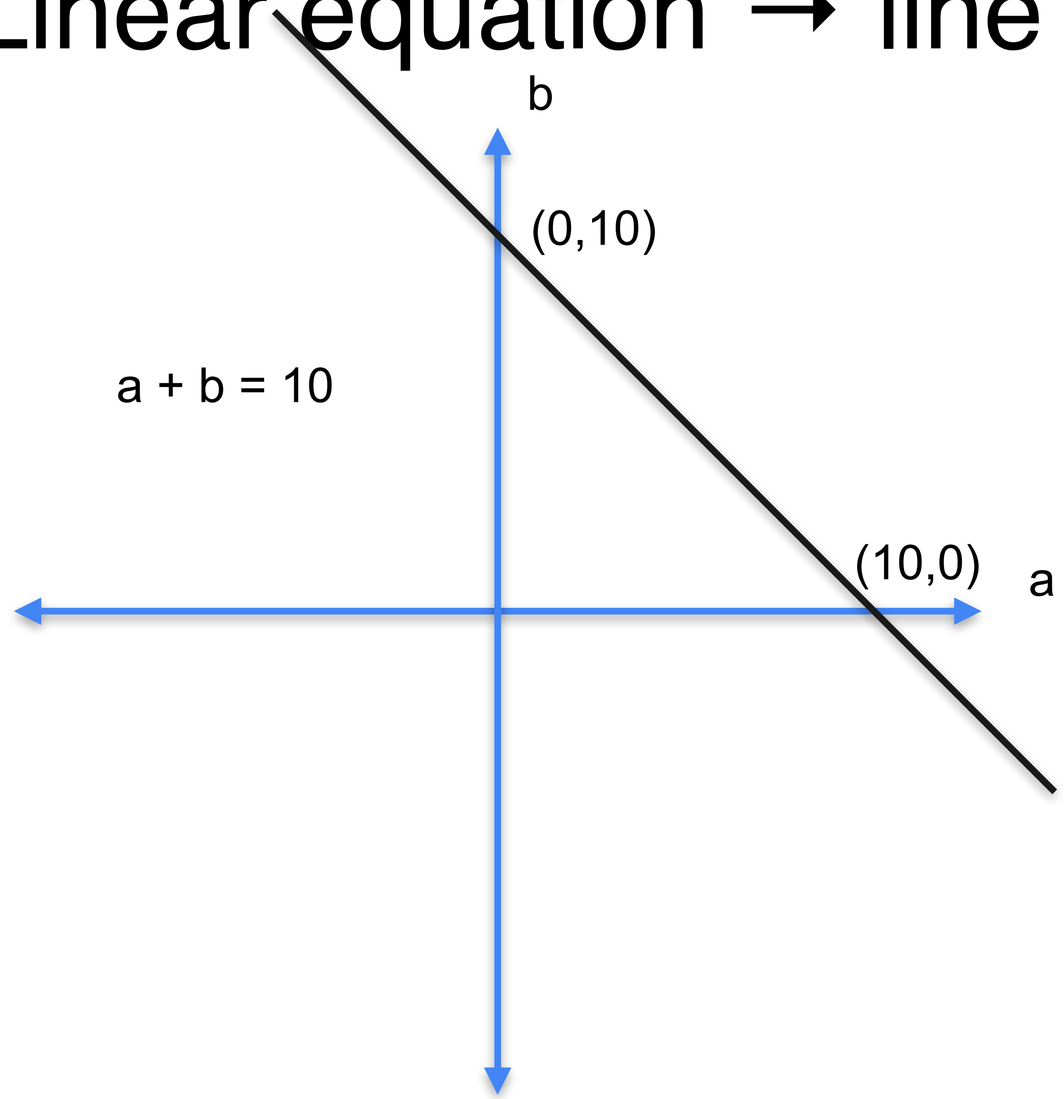


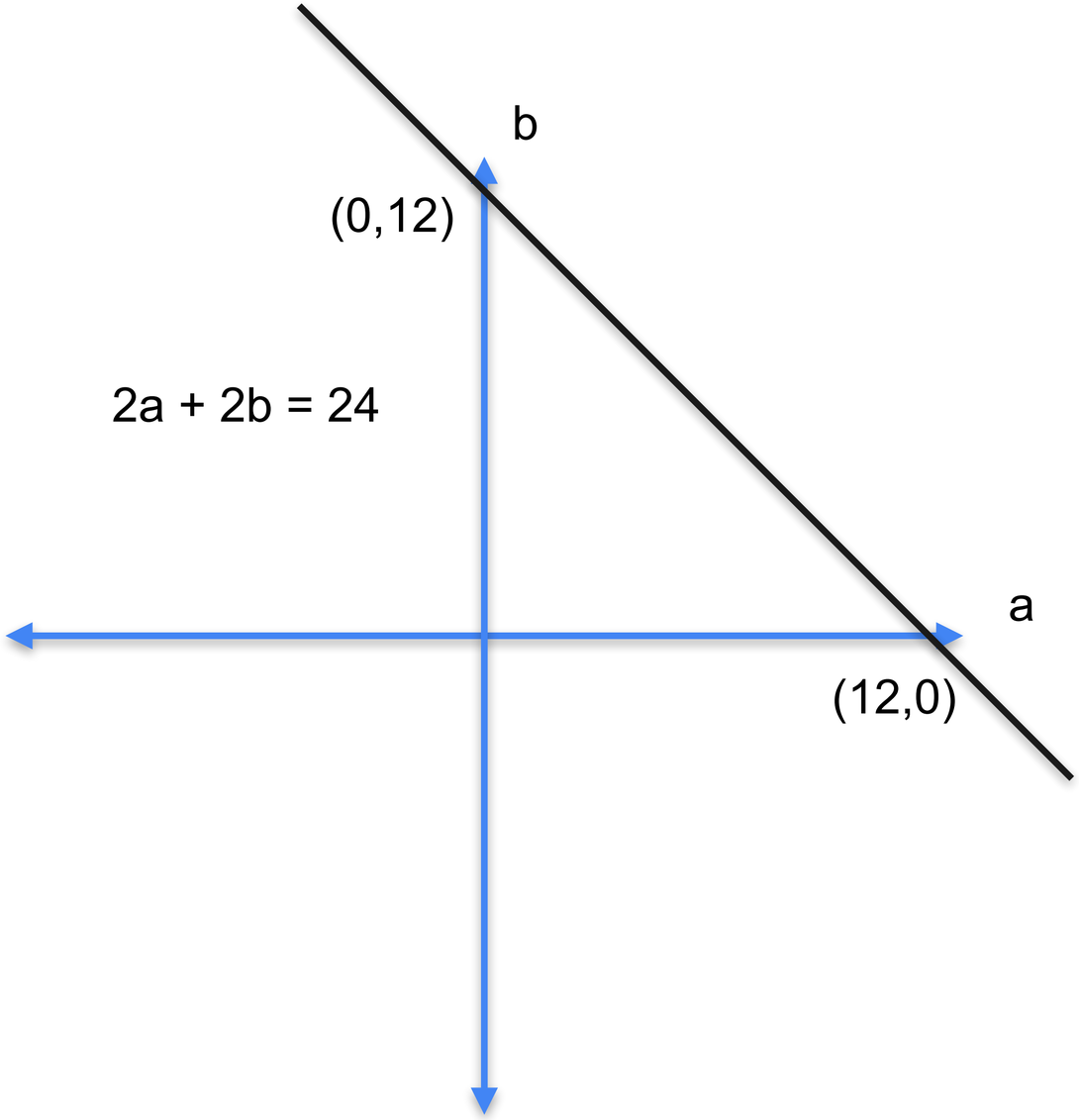

# Linear equation → line

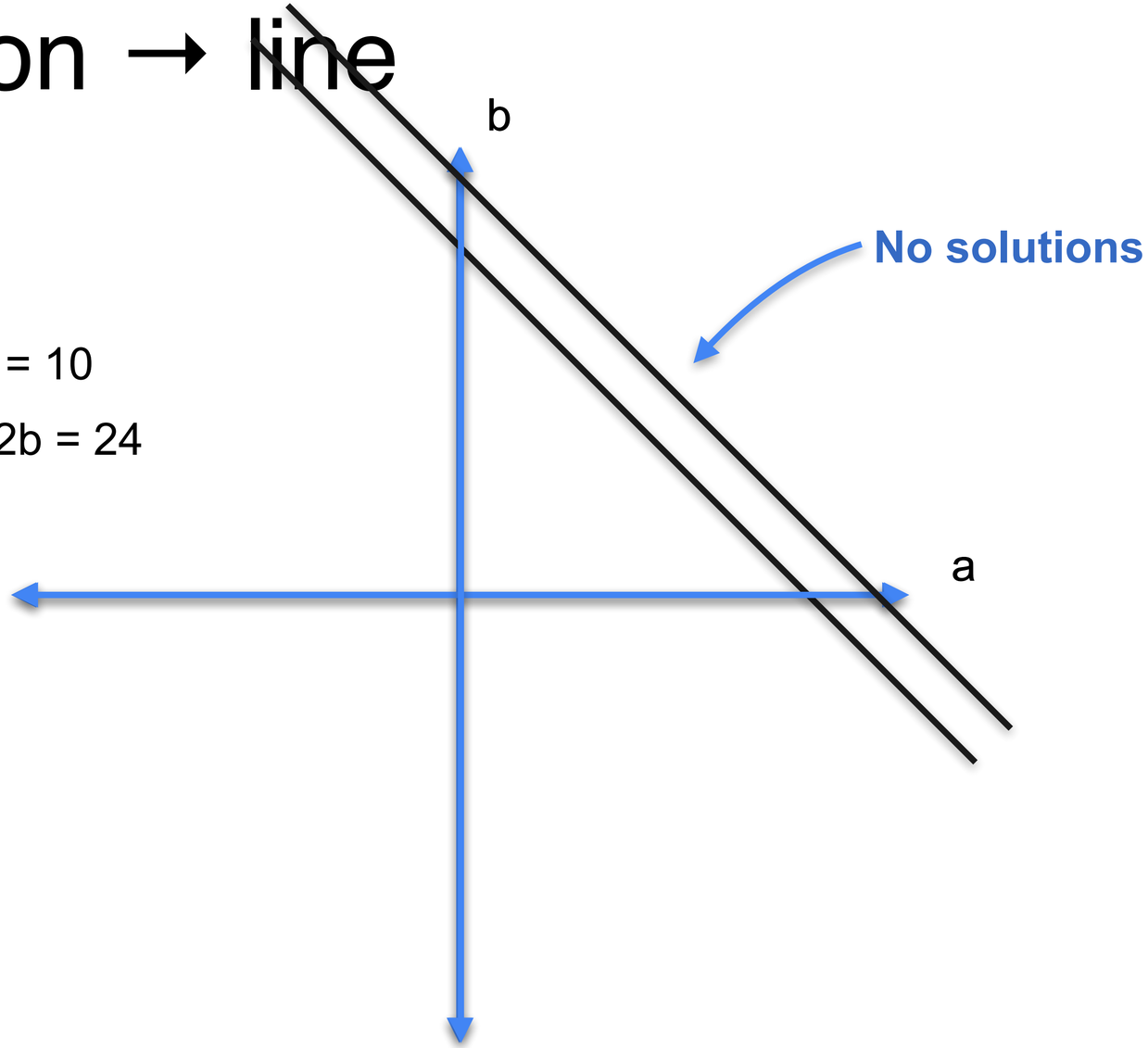

$a + b = 10$

$2a + 2b = 24$

# Systems of equations as lines

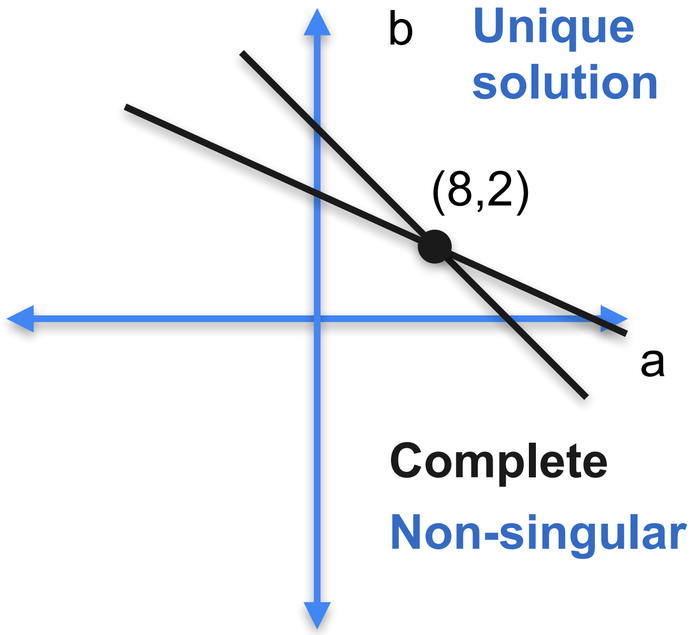

**System 1**

$a + b = 10$

$a + 2b = 12$

**Complete**

**Non-singular**

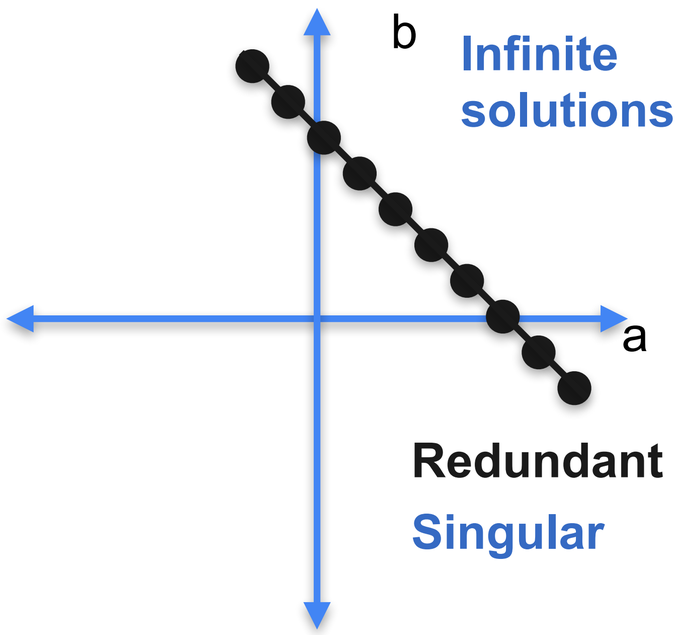

**System 2**

$a + b = 10$

$2a + 2b = 20$

**Redundant**

**Singular**

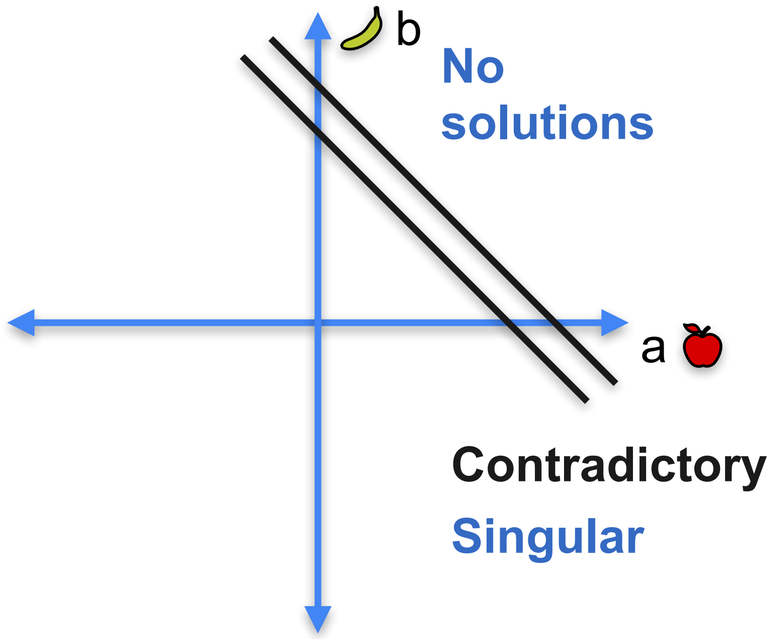

**System 3**

$a + b = 10$

$2a + 2b = 24$

**Contradictory**

**Singular**

# Quiz

**Problem 1**

Which of the following plots corresponds to the system of equations:

- 3a + 2b = 8
- 2a - b = 3

a)

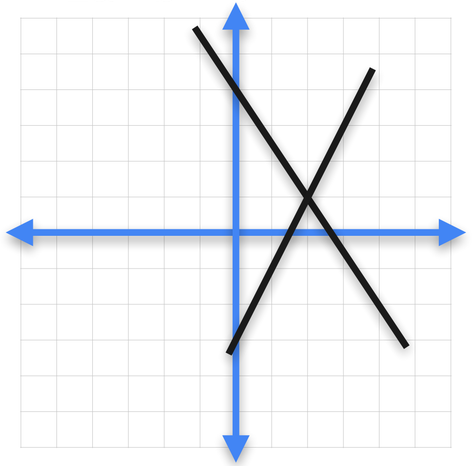

b)

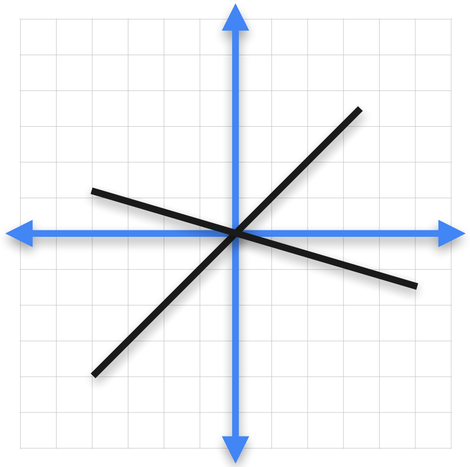

c)

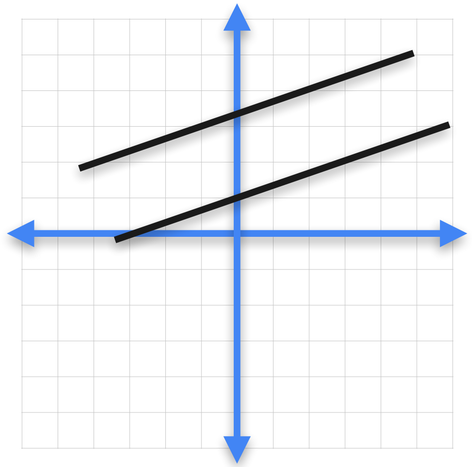

d)

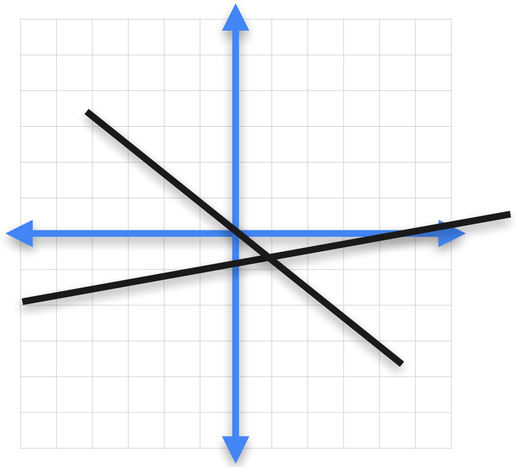

**Problem 2**

Is this system singular or non-singular?

# Solution

## Problem 1

a)

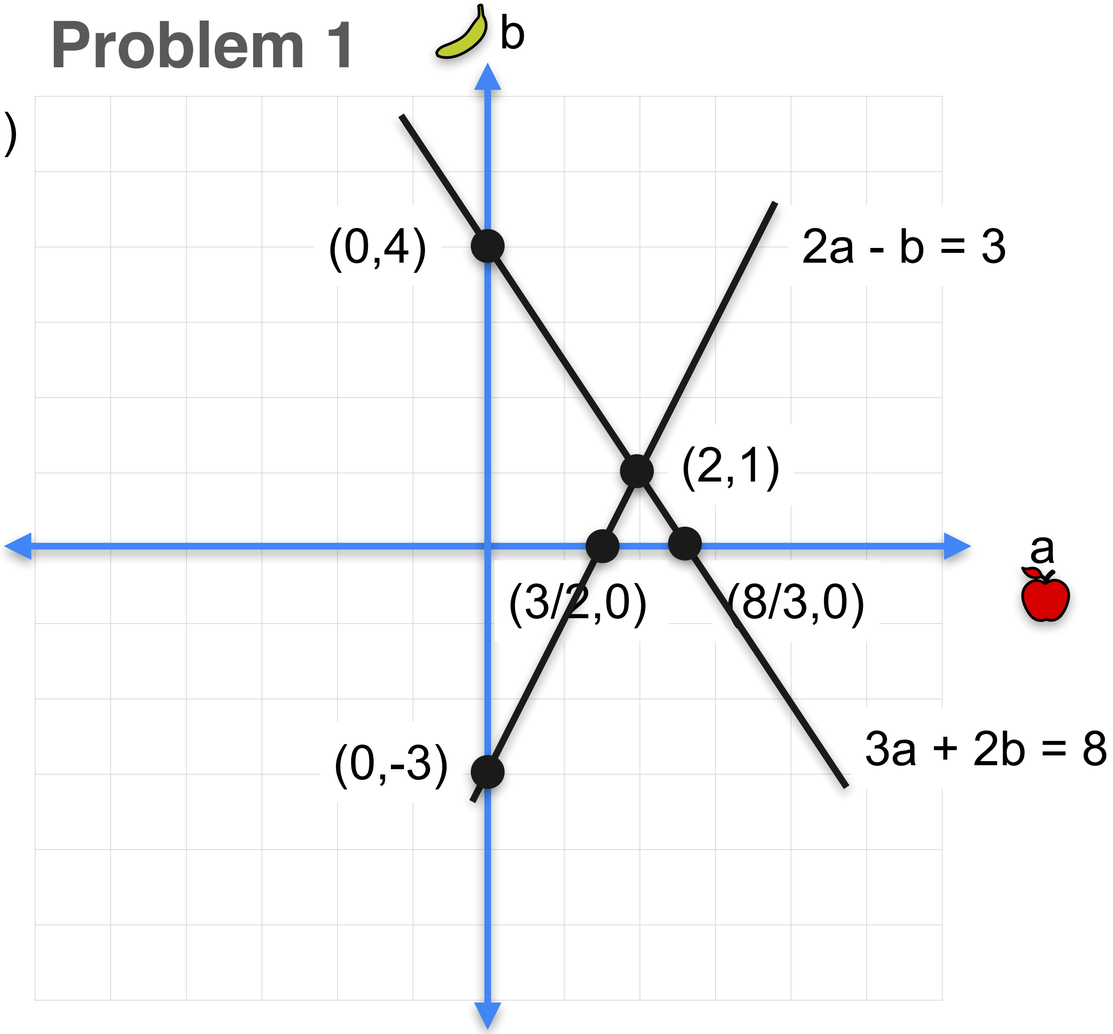


## Problem 2

Since the lines cross at a unique point, the system is non-singular.

# Linear equation in 3 variables as a plane

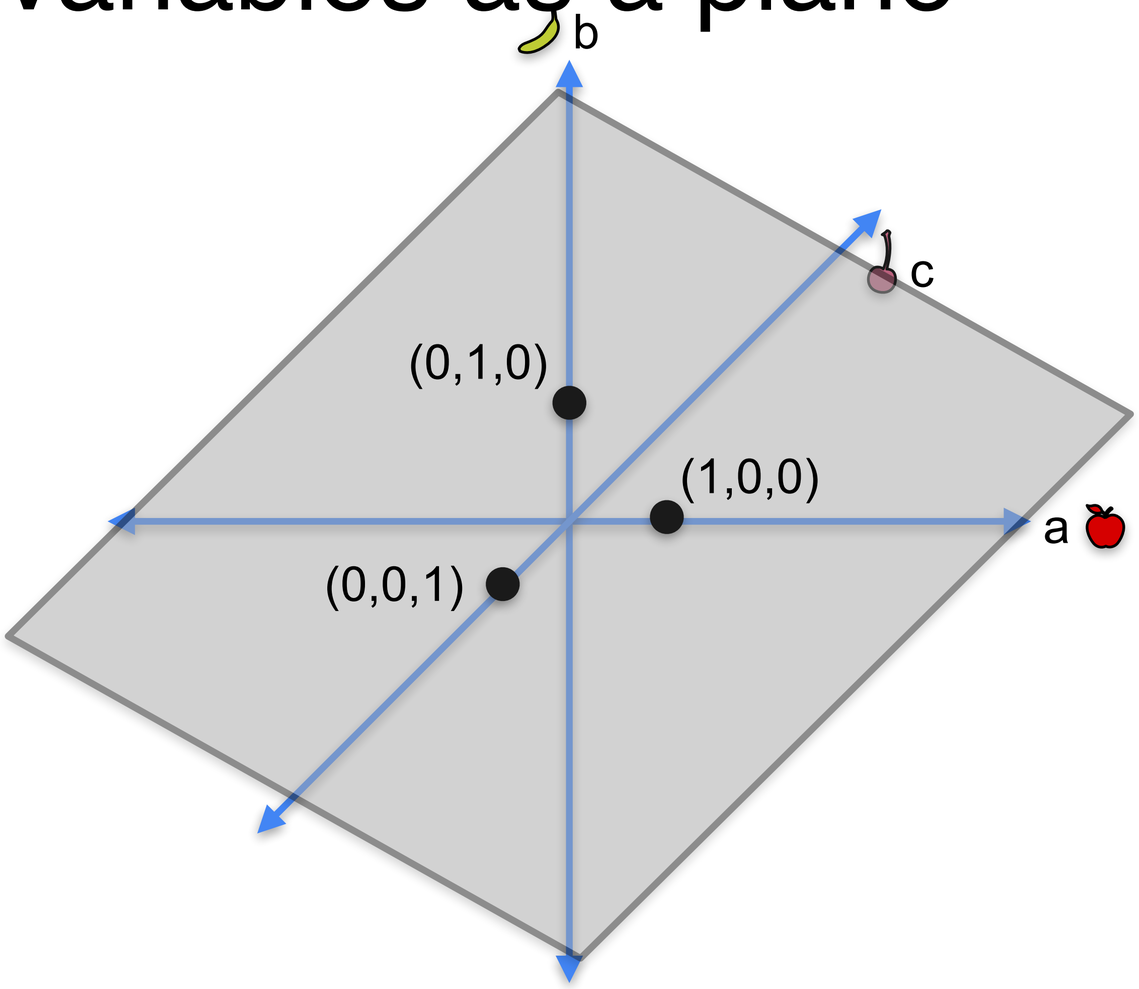

$a + b + c = 1$

$1 + 0 + 0 = 1$

$0 + 1 + 0 = 1$

$0 + 0 + 1 = 1$

# Linear equation in 3 variables as a plane

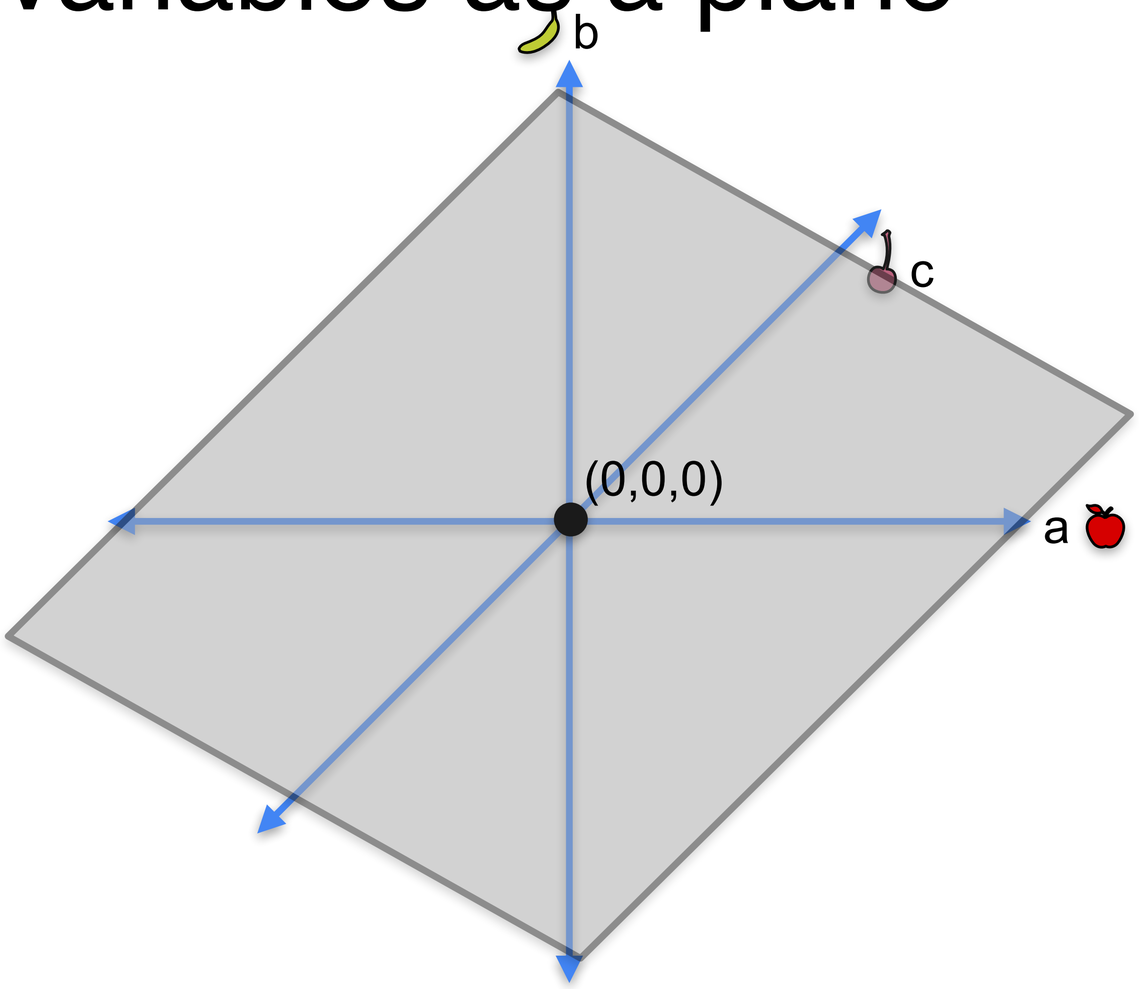

$3a - 5b + 2c = \mathbf{0}$

$3(0) + 5(0) + 2(0) = \mathbf{0}$

# System 1

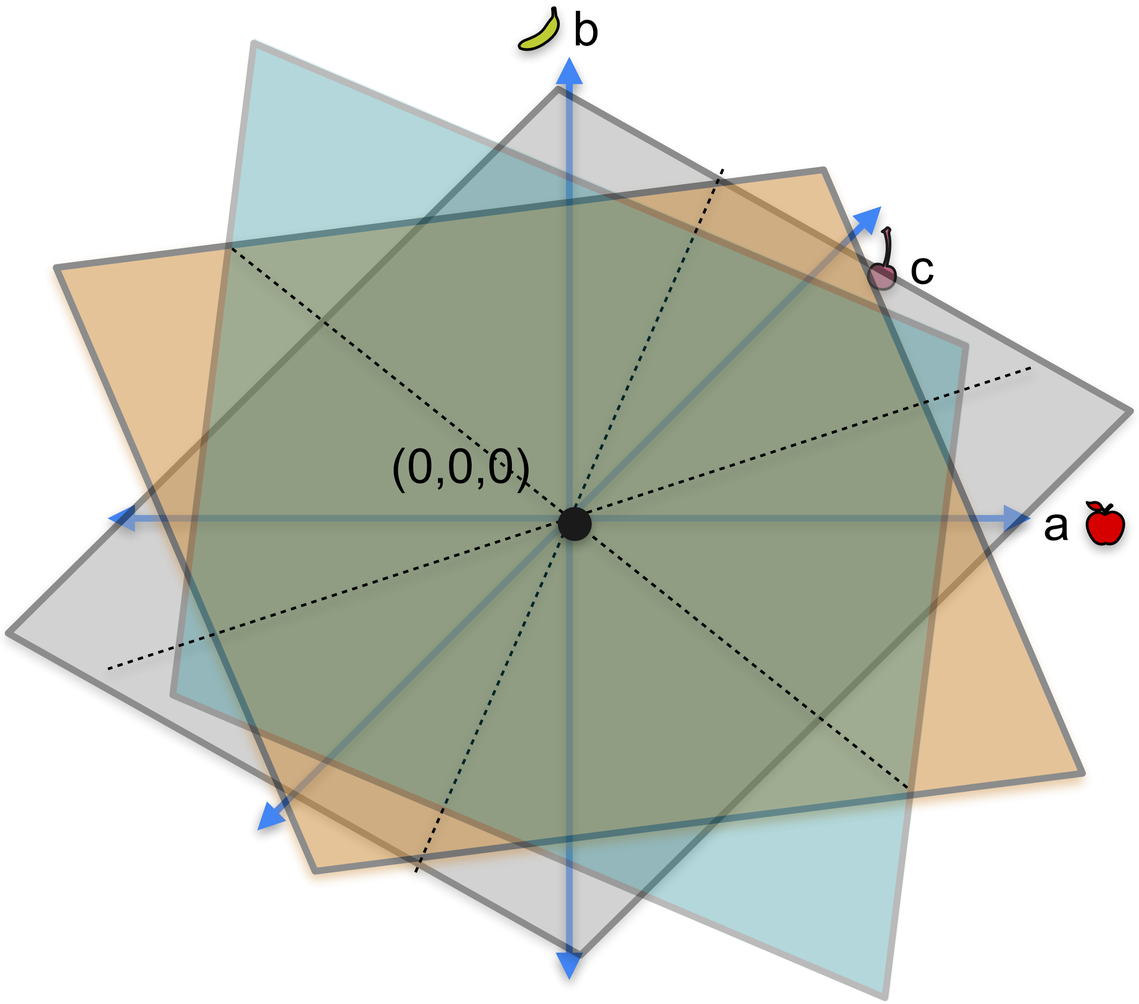

**System 1**

- $a + b + c = 0$
- $a + 2b + c = 0$
- $a + b + 2c = 0$

# System 2

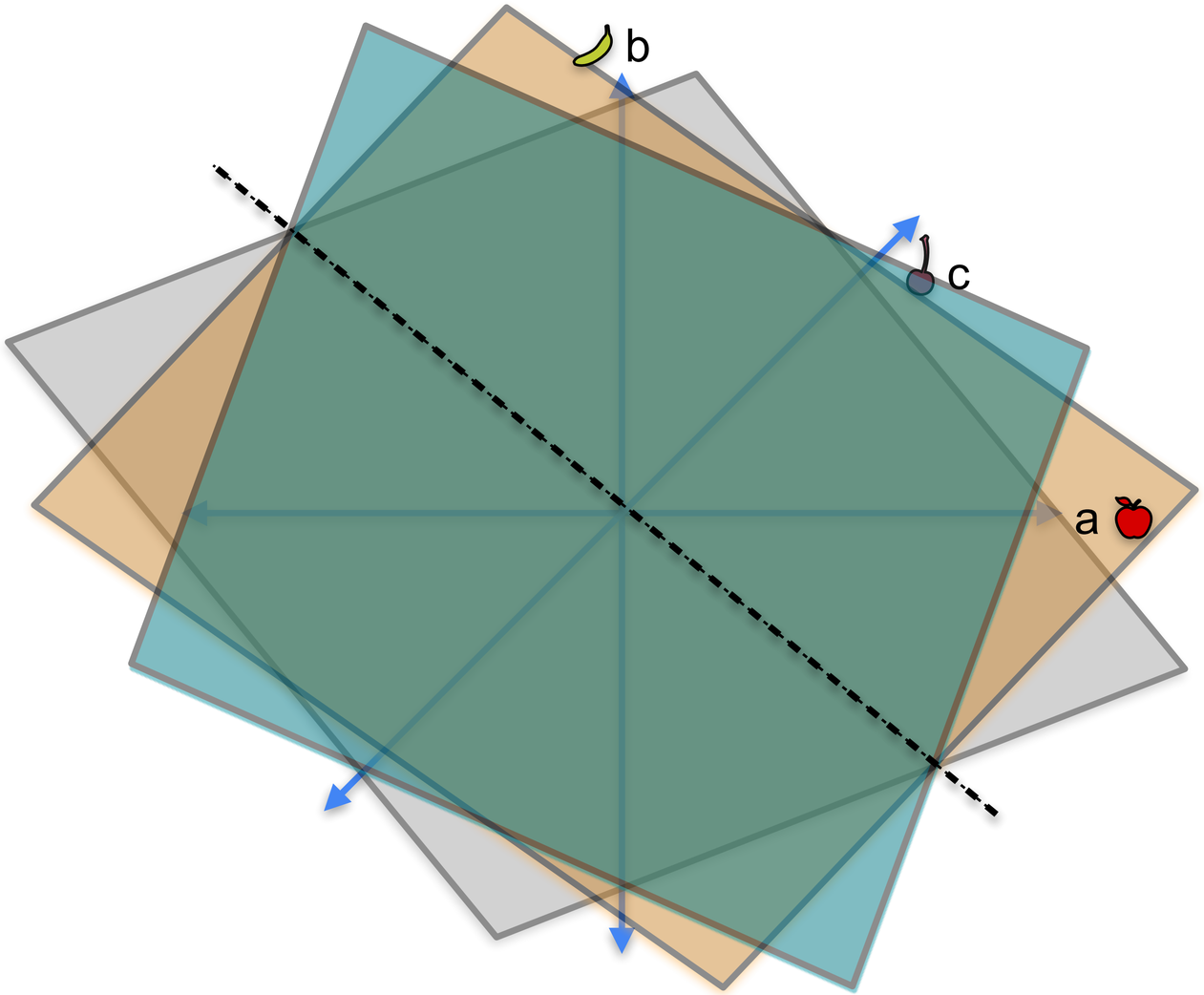

**System 2**

- $a + b + c = 0$
- $a + b + 2c = 0$
- $a + b + 3c = 0$

# System 3

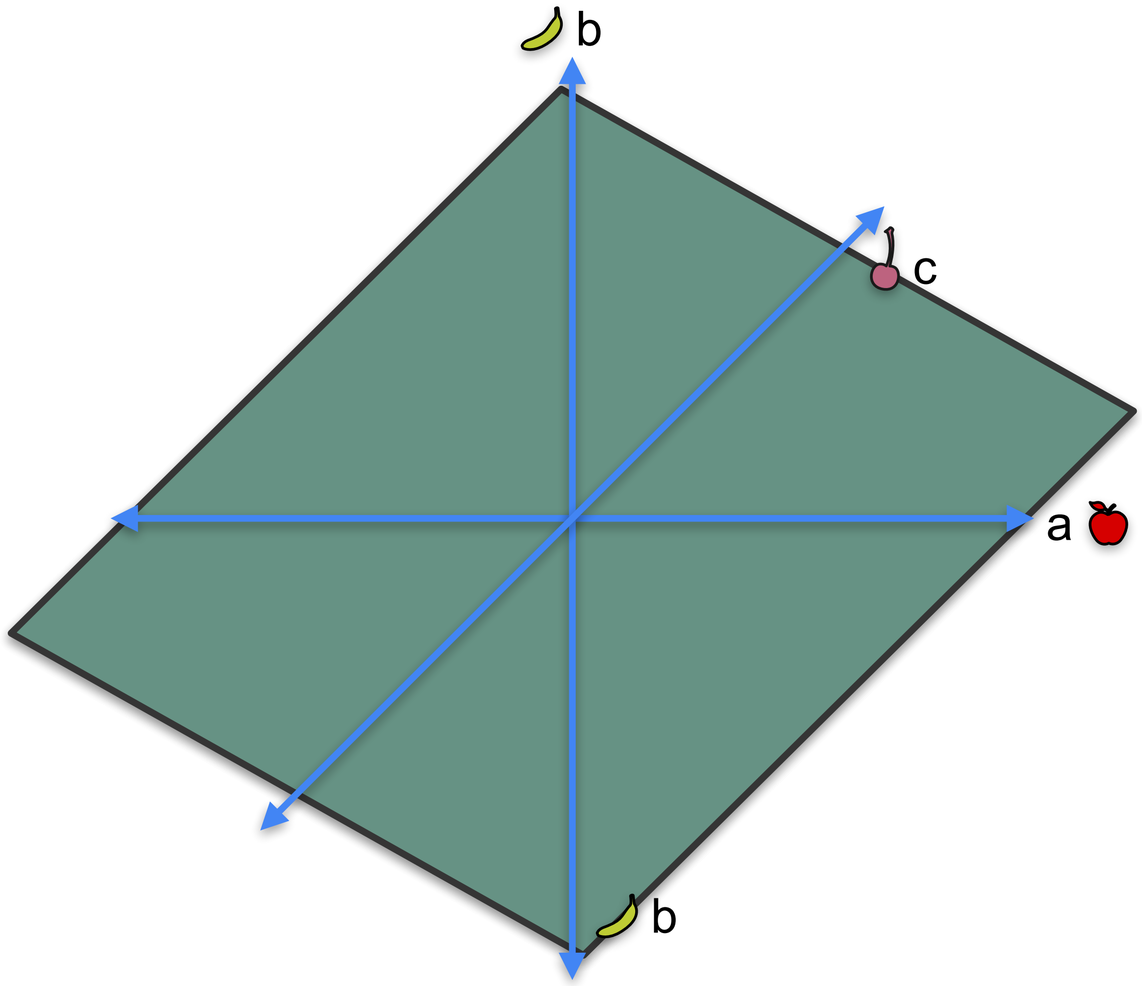

**System 3**

- $a + b + c = \mathbf{0}$
- $2a + 2b + 2c = \mathbf{0}$
- $3a + 3b + 3c = \mathbf{0}$

DeepLearning.AI

# System of Linear Equations

## A geometric notion of singularity

# Systems of equations as lines

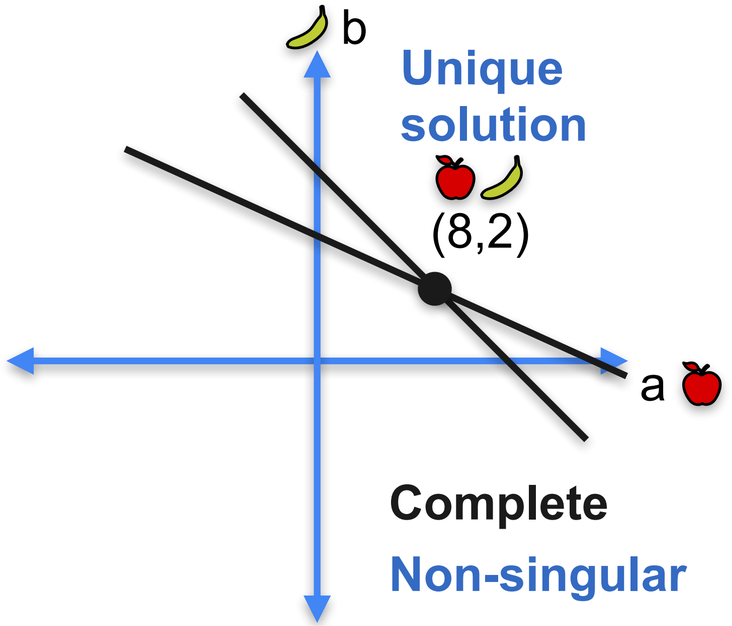

**System 1**

$$a + b = 10$$
$$a + 2b = 12$$

**Complete**

**Non-singular**

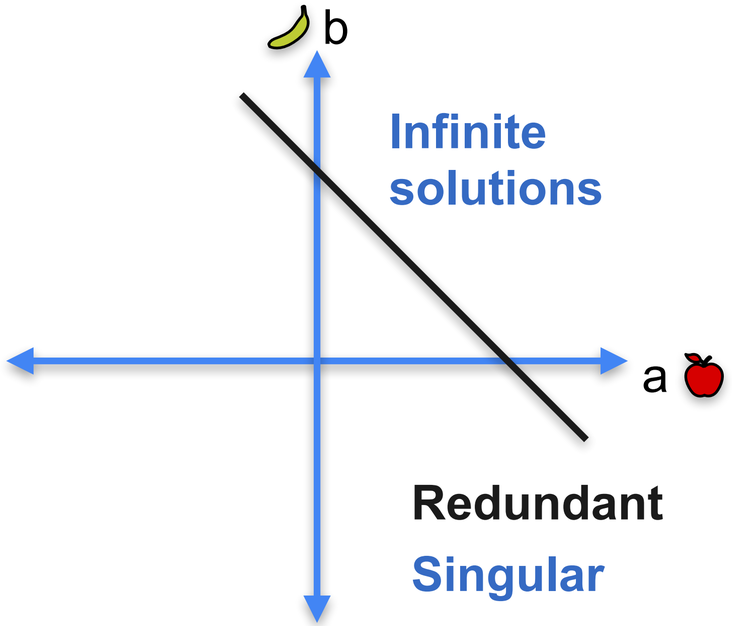

**System 2**

$$a + b = 10$$
$$2a + 2b = 20$$

**Redundant**

**Singular**

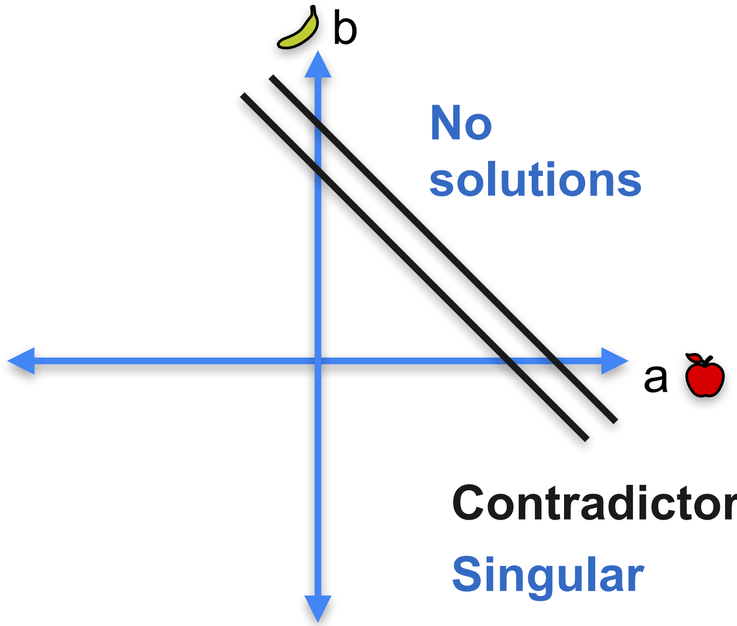

**System 3**

$$a + b = 10$$
$$2a + 2b = 24$$

**Contradictory**

**Singular**

# Systems of equations as lines

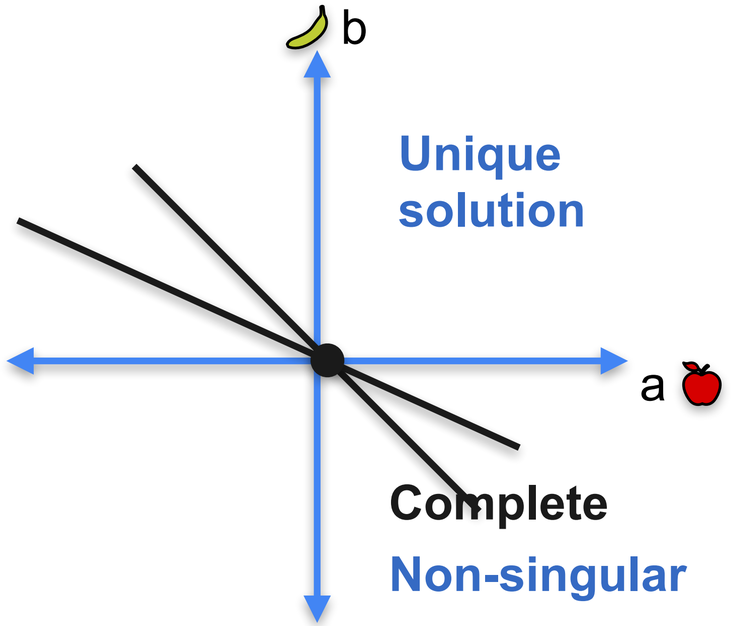

**System 1**

$$a + b = 0$$
$$a + 2b = 0$$

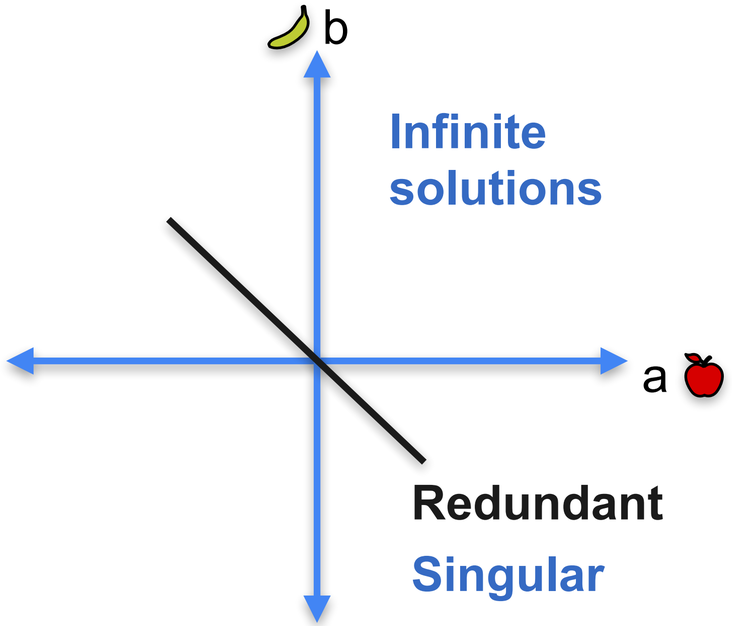

**System 2**

$$a + b = 0$$
$$2a + 2b = 0$$

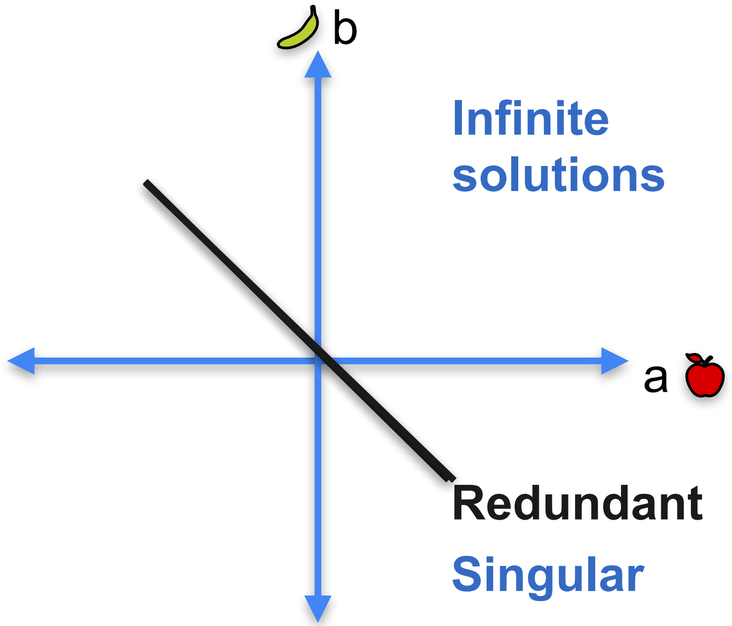

**System 3**

$$a + b = 0$$
$$2a + 2b = 0$$

DeepLearning.AI

# System of Linear Equations

## Singular vs non-singular matrices

# Systems of equations as matrices

**System 1**

$a + b = 0$

$a + 2b = 0$

| | |
|---|---|
| 1 | 1 |
| 1 | 2 |

**Non-singular system**

**Non-singular matrix**

**(Unique solution)**

**System 2**

$a + b = 0$

$2a + 2b = 0$

| | |
|---|---|
| 1 | 1 |
| 2 | 2 |

**Singular system**

**Singular matrix**

**(Infinitely many solutions)**

# Constants don’t matter for singularity

| System 1 | System 2 | System 3 | System 4 |
|---|---|---|---|
| $a + b + c = 10$ | $a + b + c = 10$ | $a + b + c = 10$ | $a + b + c = 10$ |
| $a + 2b + c = 15$ | $a + b + 2c = 15$ | $a + b + 2c = 15$ | $2a + 2b + 2c = 15$ |
| $a + b + 2c = 12$ | $a + b + 3c = 20$ | $a + b + 3c = 18$ | $3a + 3b + 3c = 20$ |
| **Unique solution** | **Infinite solutions** | **No solutions** | **Infinite solutions** |
| **Complete** | **Redundant** | **Contradictory** | **Redundant** |
| **Non-singular** | **Singular** | **Singular** | **Singular** |

# Constants don’t matter for singularity

**System 1**

$$a + b + c = 10$$
$$a + 2b + c = 15$$
$$a + b + 2c = 12$$

$$\Downarrow$$

$$a + b + c = 0$$
$$a + 2b + c = 0$$
$$a + b + 2c = 0$$

**System 2**

$$a + b + c = 10$$
$$a + b + 2c = 15$$
$$a + b + 3c = 20$$

$$\Downarrow$$

$$a + b + c = 0$$
$$a + b + 2c = 0$$
$$a + b + 3c = 0$$

**System 3**

$$a + b + c = 10$$
$$a + b + 2c = 15$$
$$a + b + 3c = 18$$

$$\Downarrow$$

$$a + b + c = 0$$
$$a + b + 2c = 0$$
$$a + b + 3c = 0$$

**System 4**

$$a + b + c = 10$$
$$2a + 2b + 2c = 20$$
$$3a + 3b + 3c = 30$$

$$\Downarrow$$

$$a + b + c = 0$$
$$2a + 2b + 2c = 0$$
$$3a + 3b + 3c = 0$$

# Constants don’t matter for singularity

**System 1**

$$a + b + c = 0$$
$$a + 2b + c = 0$$
$$a + b + 2c = 0$$

**System 2**

$$a + b + c = 0$$
$$a + b + 2c = 0$$
$$a + b + 3c = 0$$

**System 3**

$$a + b + c = 0$$
$$a + b + 2c = 0$$
$$a + b + 3c = 0$$

**System 4**

$$a + b + c = 0$$
$$2a + 2b + 2c = 0$$
$$3a + 3b + 3c = 0$$

# Constants don’t matter for singularity

**System 1**

$a + b + c = 0$
$a + 2b + c = 0$
$a + b + 2c = 0$

| | | |
|---|---|---|
| 1 | 1 | 1 |
| 1 | 2 | 1 |
| 1 | 1 | 2 |

**Non-singular**

**System 2**

$a + b + c = 0$
$a + b + 2c = 0$
$a + b + 3c = 0$

| | | |
|---|---|---|
| 1 | 1 | 1 |
| 1 | 1 | 2 |
| 1 | 1 | 3 |

**Singular**

**System 3**

$a + b + c = 0$
$a + b + 2c = 0$
$a + b + 3c = 0$

**System 4**

$a + b + c = 0$
$2a + 2b + 2c = 0$
$3a + 3b + 3c = 0$

| | | |
|---|---|---|
| 1 | 1 | 1 |
| 2 | 2 | 2 |
| 3 | 3 | 3 |

**Singular**

DeepLearning.AI

# System of Linear Equations

## Linear dependence and independence

# Linear dependence between rows

**Non-singular**

$a + b = 0$

$a + 2b = 0$

| | |
|---|---|
| 1 | 1 |
| 1 | 2 |

**No equation is a multiple of the other one**

**No row is a multiple of the other one**

**Rows are *linearly independent***

**Singular system**

$a + b = 0$

$2a + 2b = 0$

| | |
|---|---|
| 1 | 1 |
| 2 | 2 |

**Second equation is a multiple of the first one**

**Second row is a multiple of the first row**

**Rows are *linearly dependent***

# Linear dependence and independence

$a = 1$
$b = 2$
$a + b = 3$

$$
\begin{array}{rl}
 & a + 0b + 0c = 1 \\
+ & 0a + b + 0c = 2 \\
\hline
 & a + b + 0c = 3
\end{array}
$$

| | | |
|---|---|---|
| 1 | 0 | 0 |
| 0 | 1 | 0 |
| 1 | 1 | 0 |

Row 1 + Row 2 = Row 3

Row 3 **depends** on rows 1 and 2

Rows are **linearly dependent**

# Linear dependence and independence

$$
\begin{aligned}
a + b + c &= 0 \\
2a + 2b + 2c &= 0 \\
3a + 3b + 3c &= 0
\end{aligned}
$$

$$
\begin{array}{rl}
 & a + b + c = 0 \\
+ & 2a + 2b + 2c = 0 \\
\hline
 & 3a + 3b + 3c = 0
\end{array}
$$

| | | |
|---|---|---|
| 1 | 1 | 1 |
| 2 | 2 | 2 |
| 3 | 3 | 3 |

Row 1 + Row 2 = Row 3

Row 3 **depends** on rows 1 and 2

Rows are **linearly dependent**

# Linear dependence and independence

$$a + b + c = 0$$
$$a + b + 2c = 0$$
$$a + b + 3c = 0$$

$$a + b + c = 0$$
$$+ \quad a + b + 3c = 0$$
$$2a + 2b + 4c = 0$$
$$\div 2$$
$$a + b + 2c = 0$$

| | | |
|---|---|---|
| 1 | 1 | 1 |
| 1 | 1 | 2 |
| 1 | 1 | 3 |

Average of Row 1 and Row 3 is Row 2
Row 2 **depends** on rows 1 and 3

Rows are **linearly dependent**

# Linear dependence and independence

$a + b + c = 0$
$a + 2b + c = 0$
$a + b + 2c = 0$

No relations between equations

| | | |
|---|---|---|
| 1 | 1 | 1 |
| 1 | 2 | 1 |
| 1 | 1 | 2 |

No relations between rows

Rows are **linearly independent**

# Quiz: Linear dependence and independence

**Problem:** Determine if the following matrices have linearly dependent or independent rows

| | | |
|---|---|---|
| 1 | 0 | 1 |
| 0 | 1 | 0 |
| 3 | 2 | 3 |

| | | |
|---|---|---|
| 1 | 1 | 1 |
| 1 | 1 | 2 |
| 0 | 0 | -1 |

| | | |
|---|---|---|
| 1 | 1 | 1 |
| 0 | 2 | 2 |
| 0 | 0 | 3 |

| | | |
|---|---|---|
| 1 | 2 | 5 |
| 0 | 3 | -2 |
| 2 | 4 | 10 |

# Solution: Linear dependence and independence

**Problem:** Determine if the following matrices have linear dependent or independent rows

| | | |
|---|---|---|
| 1 | 0 | 1 |
| 0 | 1 | 0 |
| 3 | 2 | 3 |

3Row1 + 2Row2 = Row3

**Dependent (singular)**

| | | |
|---|---|---|
| 1 | 1 | 1 |
| 1 | 1 | 2 |
| 0 | 0 | -1 |

Row1 - Row2 = Row3

**Dependent (singular)**

| | | |
|---|---|---|
| 1 | 1 | 1 |
| 0 | 2 | 2 |
| 0 | 0 | 3 |

No relations

**Independent (Non-singular)**

| | | |
|---|---|---|
| 1 | 2 | 5 |
| 0 | 3 | -2 |
| 2 | 4 | 10 |

2Row1 = Row3

**Dependent (singular)**

DeepLearning.AI

# System of Linear Equations

## The determinant

# Linear dependence between rows

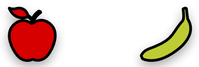

**Non-singular matrix**

| | |
|---|---|
| 1 | 1 |
| 1 | 2 |

| | | | | | |
|---|---|---|---|---|---|
| 1 | 1 | x ? | = | 1 | 2 |

**Rows linearly independent**

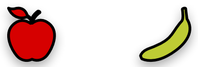

**Singular matrix**

| | |
|---|---|
| 1 | 1 |
| 2 | 2 |

| | | | | | |
|---|---|---|---|---|---|
| 1 | 1 | x 2 | = | 2 | 2 |

**Rows linearly dependent**

# Determinant

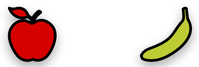

| | |
|---|---|
| a | b |
| c | d |

**Determinant** $= ad - bc$

a b
d c

-

**Matrix is singular if**

| | | | | | |
|---|---|---|---|---|---|
| a | b | * k | = | c | d |

$ak = c$

$bk = d$

$\frac{c}{a} = \frac{d}{b} = k$

$ad = bc$

**Determinant**

$ad - bc = 0$

# Determinant

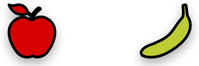

**Non-singular matrix**

| | |
|---|---|
| 1 | 1 |
| 1 | 2 |

**Determinant**

$$\begin{matrix} 1 & \\ & 2 \end{matrix} - \begin{matrix} & 1 \\ 1 & \end{matrix}$$

$$1 \cdot 2 - 1 \cdot 1 = 1$$

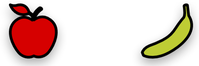

**Singular matrix**

| | |
|---|---|
| 1 | 1 |
| 2 | 2 |

**Determinant**

$$\begin{matrix} 1 & \\ & 2 \end{matrix} - \begin{matrix} & 1 \\ 2 & \end{matrix}$$

$$1 \cdot 2 - 2 \cdot 1 = 0$$

# Determinant and singularity

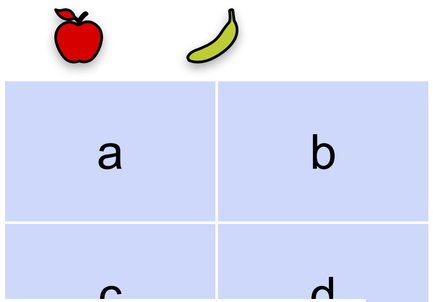


**Matrix is singular**

$$ad - bc$$

**Determinant is zero**

# Quiz: Determinant

**Problem 1:** Find the determinant of the following matrices

**Matrix 1**

| | |
|---|---|
| 5 | 1 |
| -1 | 3 |

**Matrix 2**

| | |
|---|---|
| 2 | -1 |
| -6 | 3 |

e these matrices singular or non-singular?

# Solutions: Determinant

**Matrix 1:** det = $5 \cdot 3 - 1 \cdot (-1) = 15 + 1 = 16$

| | |
|---|---|
| 5 | 1 |
| -1 | 3 |

**Non-singular**

**Matrix 2:** det = $2 \cdot 3 - (-1) \cdot (-6) = 6 - 6 = 0$

| | |
|---|---|
| 2 | -1 |
| -6 | 3 |

**Singular**

# Diagonals in a 3x3 matrix

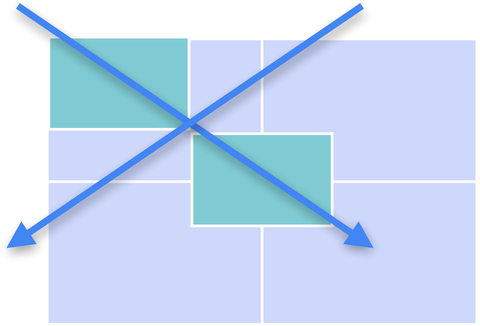

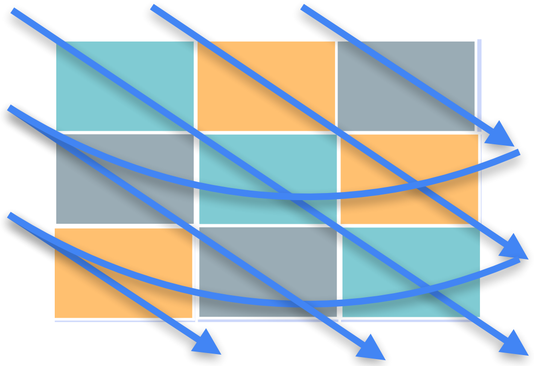

# Determinant

Add

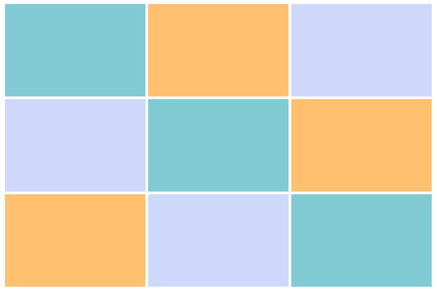

Subtract

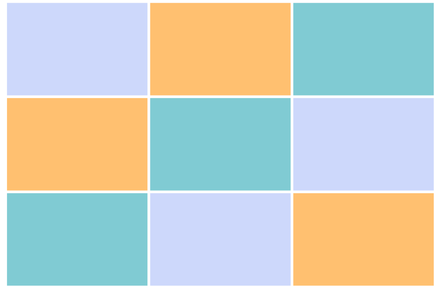

# The determinant

| | | |
|---|---|---|
| 1 | 1 | 1 |
| 1 | 2 | 1 |
| 1 | 1 | 2 |

# The determinant

| | | |
|---|---|---|
| 1 | 1 | 1 |
| 1 | 2 | 1 |
| 1 | 1 | 2 |

| | | |
|---|---|---|
| 1 | | |
| | 2 | |
| | | 2 |

$$+ \quad 1 \cdot 2 \cdot 2$$

# The determinant

| | | |
|---|---|---|
| 1 | 1 | 1 |
| 1 | 2 | 1 |
| 1 | 1 | 2 |

| | | |
|---|---|---|
| 1 | | |
| | 2 | |
| | | 2 |

$$+ \; 1 \cdot 2 \cdot 2$$

| | | |
|---|---|---|
| | | 1 |
| | | 1 |
| 1 | | |

$$+ \; 1 \cdot 1 \cdot 1$$

# The determinant

| | | |
|---|---|---|
| 1 | 1 | 1 |
| 1 | 2 | 1 |
| 1 | 1 | 2 |

| | | |
|---|---|---|
| 1 | | |
| | 2 | |
| | | 2 |

$$+ \; 1 \cdot 2 \cdot 2$$

| | | |
|---|---|---|
| | 1 | |
| | | 1 |
| 1 | | |

$$+ \; 1 \cdot 1 \cdot 1$$

| | | |
|---|---|---|
| | | 1 |
| 1 | | |
| | 1 | |

$$+ \; 1 \cdot 1 \cdot 1$$

# The determinant

| | | |
|---|---|---|
| 1 | 1 | 1 |
| 1 | 2 | 1 |
| 1 | 1 | 2 |

| | | |
|---|---|---|
| 1 | | |
| | 2 | |
| | | 2 |

$$+ \; 1 \cdot 2 \cdot 2$$

| | | |
|---|---|---|
| | 1 | |
| | | 1 |
| 1 | | |

$$+ \; 1 \cdot 1 \cdot 1$$

| | | |
|---|---|---|
| | | 1 |
| 1 | | |
| | 1 | |

$$+ \; 1 \cdot 1 \cdot 1$$

| | | |
|---|---|---|
| | | 1 |
| | 2 | |
| 1 | | |

$$- \; 1 \cdot 2 \cdot 1$$

# The determinant

| | | |
|---|---|---|
| 1 | 1 | 1 |
| 1 | 2 | 1 |
| 1 | 1 | 2 |

| | | |
|---|---|---|
| 1 | | |
| | 2 | |
| | | 2 |

$$+ \; 1 \cdot 2 \cdot 2$$

| | | |
|---|---|---|
| | 1 | |
| | | 1 |
| 1 | | |

$$+ \; 1 \cdot 1 \cdot 1$$

| | | |
|---|---|---|
| | | 1 |
| 1 | | |
| | 1 | |

$$+ \; 1 \cdot 1 \cdot 1$$

| | | |
|---|---|---|
| | | 1 |
| | 2 | |
| 1 | | |

$$- \; 1 \cdot 2 \cdot 1$$

| | | |
|---|---|---|
| 1 | | |
| | | 1 |
| | 1 | |

$$- \; 1 \cdot 1 \cdot 1$$

# The determinant

| | | |
|---|---|---|
| 1 | 1 | 1 |
| 1 | 2 | 1 |
| 1 | 1 | 2 |

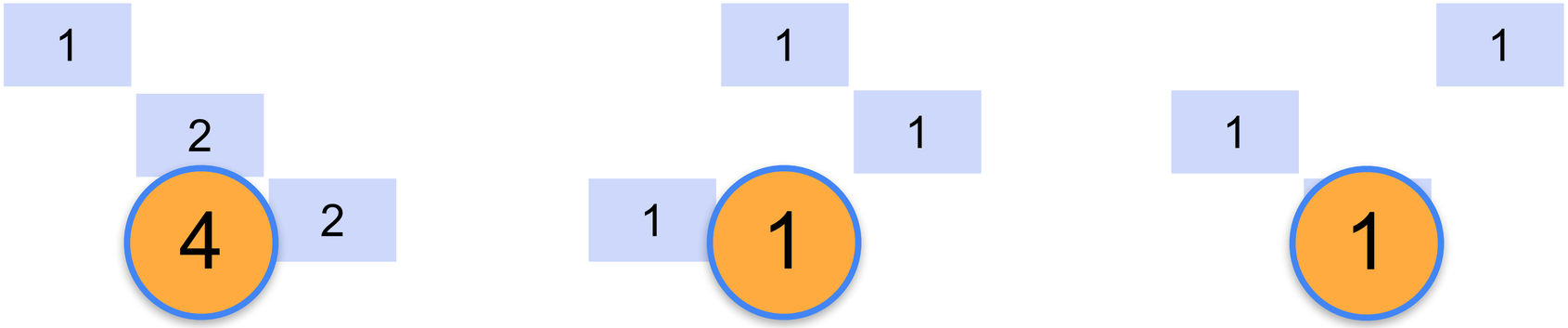


$+ \quad 1 \cdot 2 \cdot 2$ $\qquad$ $+ \quad 1 \cdot 1 \cdot 1$ $\qquad$ $+ \quad 1 \cdot 1 \cdot 1$

Det = 4+1+1
-2-1-2

= 1

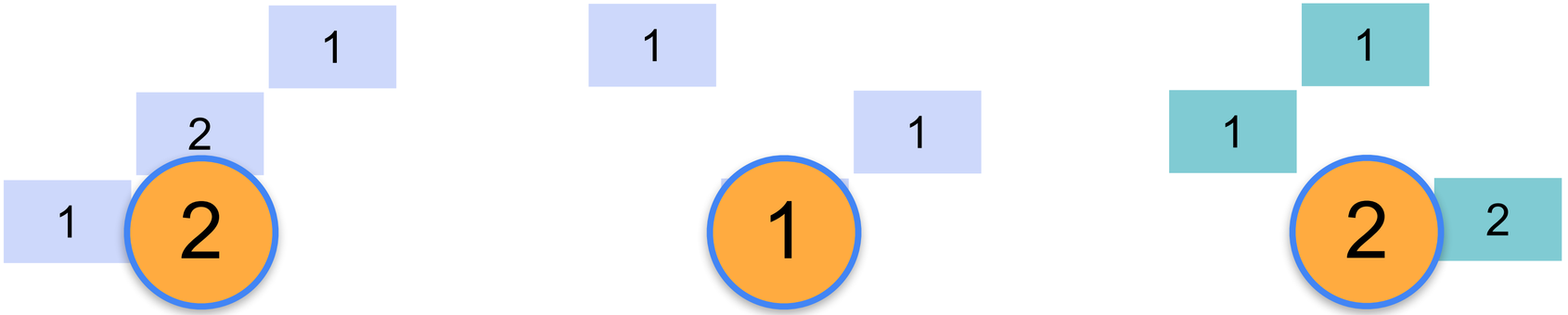


$- \quad 1 \cdot 2 \cdot 1$ $\qquad$ $- \quad 1 \cdot 1 \cdot 1$ $\qquad$ $- \quad 1 \cdot 1 \cdot 2$

# Quiz: Determinants

**Problem:** Find the determinant of the following matrices (from the previous quiz). Verify that those with determinant 0 are precisely the singular matrices.

| | | |
|---|---|---|
| 1 | 0 | 1 |
| 0 | 1 | 0 |
| 3 | 3 | 3 |

| | | |
|---|---|---|
| 1 | 1 | 1 |
| 1 | 1 | 2 |
| 0 | 0 | -1 |

| | | |
|---|---|---|
| 1 | 1 | 1 |
| 0 | 2 | 2 |
| 0 | 0 | 3 |

| | | |
|---|---|---|
| 1 | 2 | 5 |
| 0 | 3 | -2 |
| 2 | 4 | 10 |

# Solution: Determinants

**Problem:** Find the determinant of the following matrices (from the previous quiz). Verify that those with determinant 0 are precisely the singular matrices.

| | | |
|---|---|---|
| 1 | 0 | 1 |
| 0 | 1 | 0 |
| 3 | 3 | 3 |

Determinant = 0

**Singular**

| | | |
|---|---|---|
| 1 | 1 | 1 |
| 1 | 1 | 2 |
| 0 | 0 | -1 |

Determinant = 0

**Singular**

| | | |
|---|---|---|
| 1 | 1 | 1 |
| 0 | 2 | 2 |
| 0 | 0 | 3 |

Determinant = 6

**Non-singular**

| | | |
|---|---|---|
| 1 | 2 | 5 |
| 0 | 3 | -2 |
| 2 | 4 | 10 |

Determinant = 0

**Singular**

# The determinant

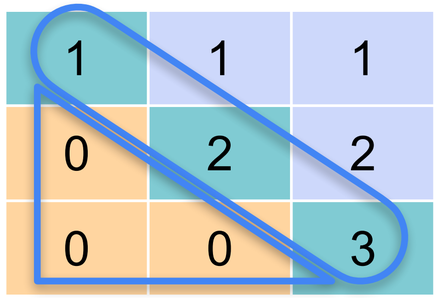


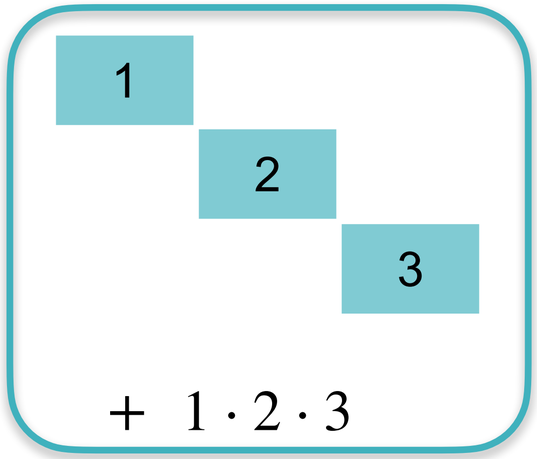


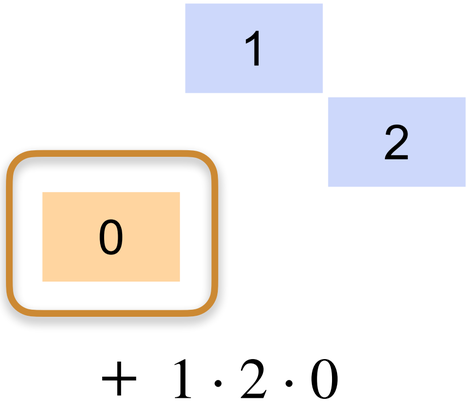


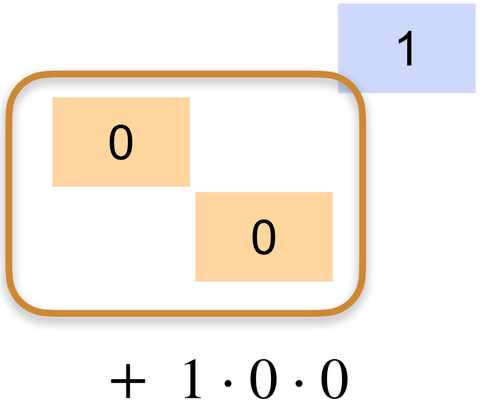


Det = 6+0+0-0-0-0

= 6

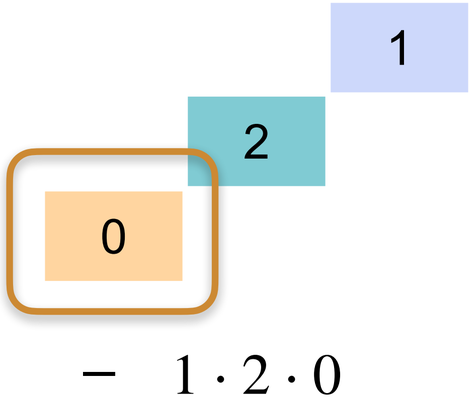


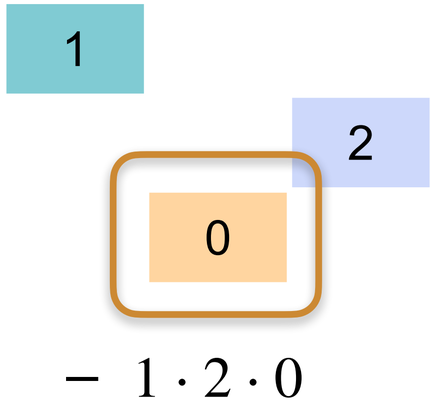


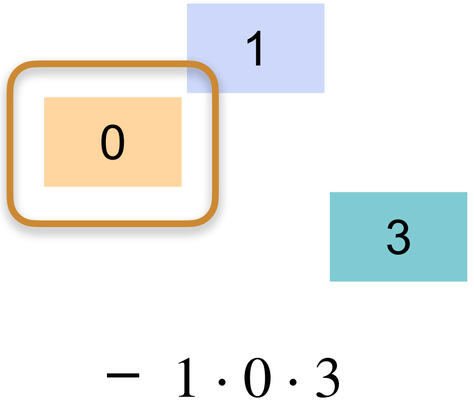

# The determinant

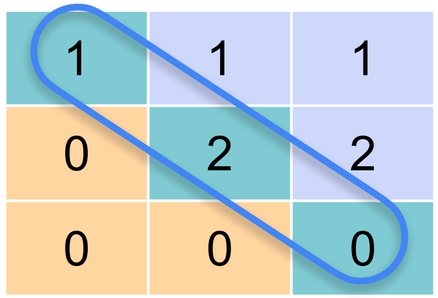


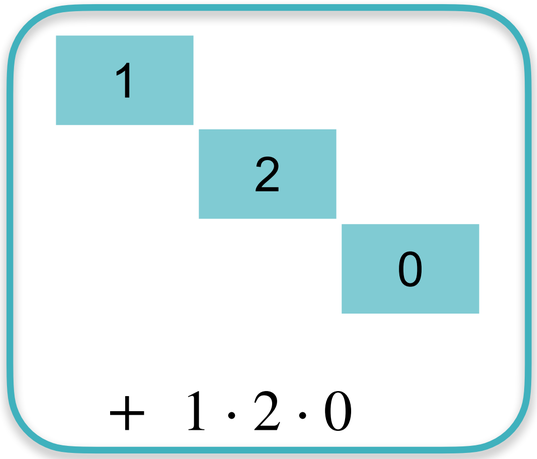


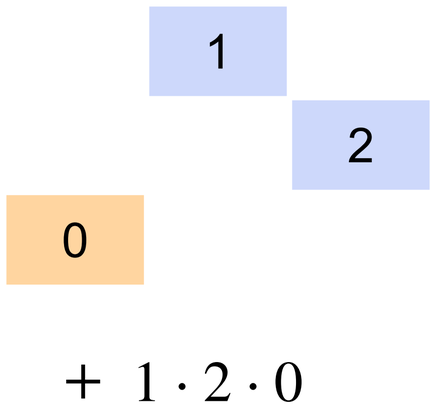


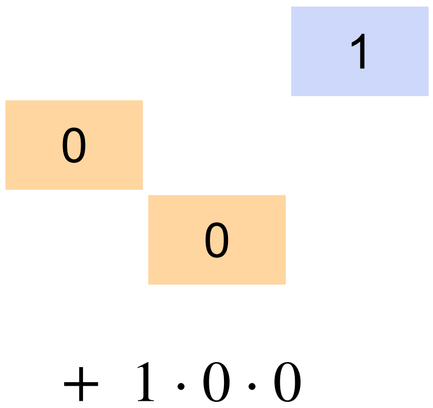


Det = 0+0+0-0-0-0

= 0

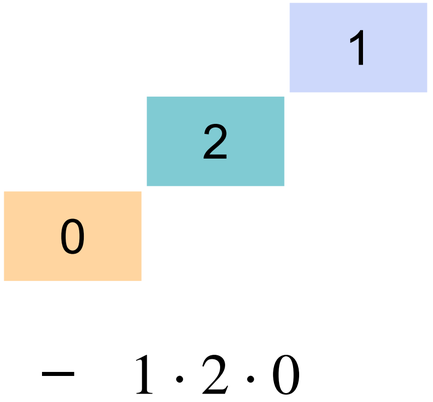


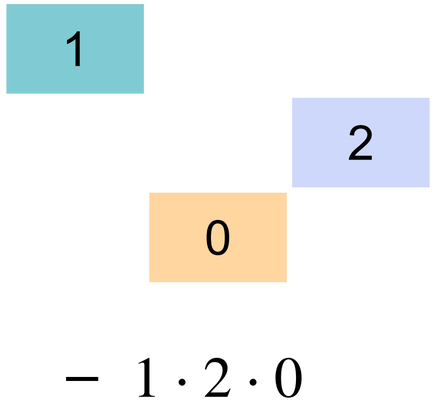


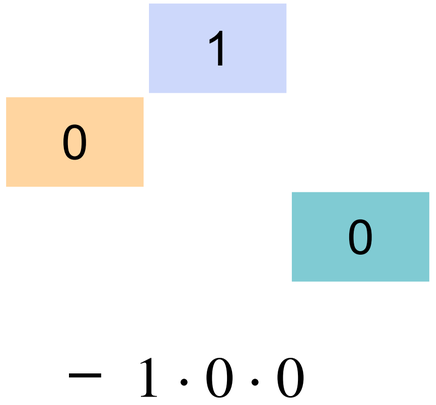

DeepLearning.AI

# System of Linear Equations

## Conclusion