Name_____ Date_____

Write the fraction shown in each container

1) _____

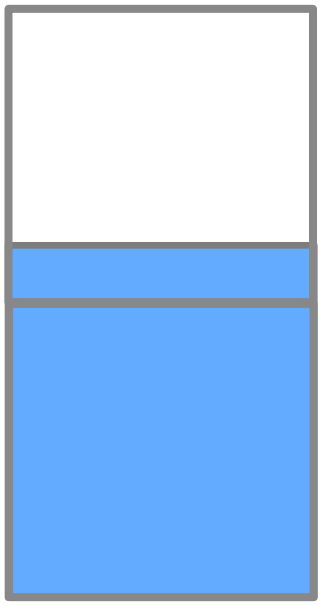

2) _____

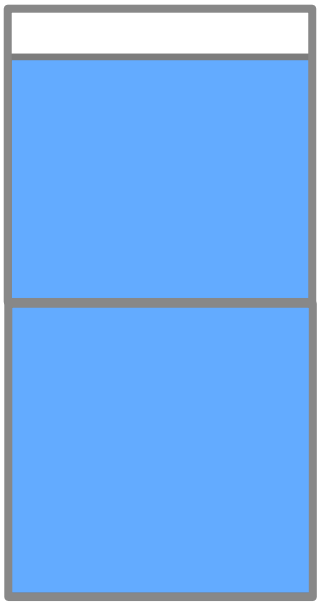

3) _____

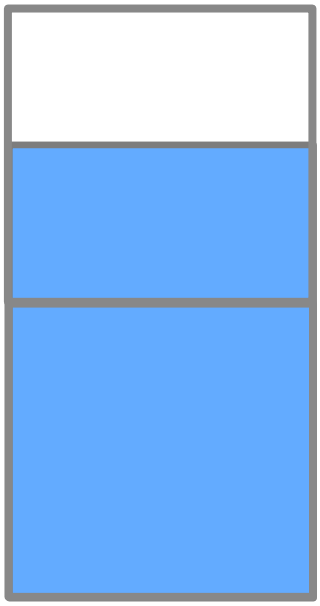

Tell about a strategy you used:

Use the squares to draw the fraction on the left.

4)

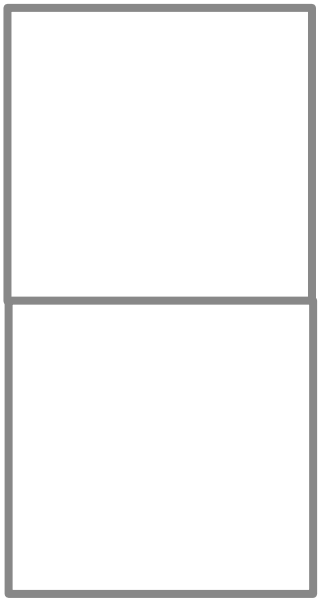

$\frac{10}{9}$

5)

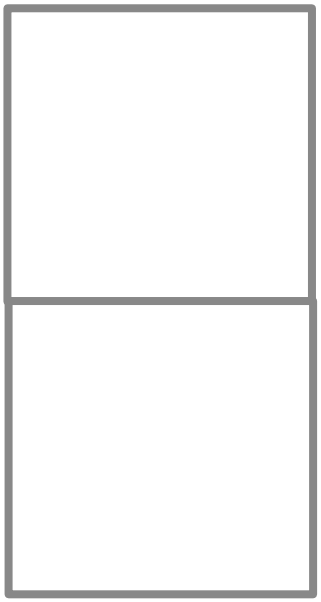

$\frac{13}{7}$

6)

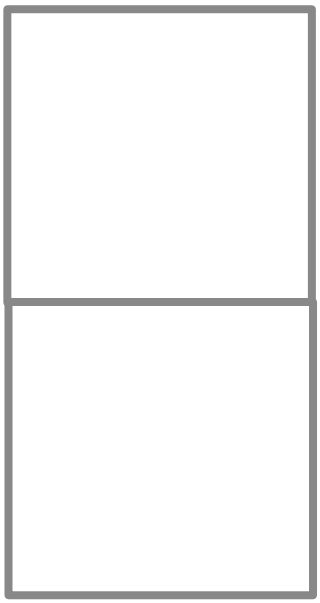

$\frac{8}{6}$

Tell about a strategy you used: