Department of Computer Science
Faculty of Computing
UNIVERSITI TEKNOLOGI MALAYSIA

SUBJECT NAME: DIGITAL LOGIC SUBJECT

CODE: SECR1013

SEMESTER: 01

LAB TITLE: LAB 2: COMBINATIONAL DIGITAL CIRCUIT DESIGN SIMULATION USING DEEDS SIMULATOR

GROUP MEMBER : 1. Name: HARITZ HAYKAL BIN NAZRUL HISHAM

Email: haritzhaykal@graduate.utm.my

2. Name:MUHAMMAD AL-HAKIMI HAIKAL BIN ROMI SABIHIN

Email: alhakimihaikal4106@gmail.com

SUBMITTED DATE: _____

COMMENTS:

MARKS:

Lab # 2

Combinational Digital Circuit Design Simulation Using Deeds Simulator

A. Objective

i) To expose student with producing digital logic circuit, generating truth table and Timing Diagram with Deeds Simulator ii) To expose student with a complete cycle process of a combinatorial circuit design and simulate with Deeds Simulator

B. Material

Install Deeds Software for Windows

C. Introduction

Deeds Simulator

The Digital Circuit Simulator ***d-DcS*** appears to the user as a graphical schematic editor, with a library of simplified logic components, specialized toward pedagogical needs and not describing specific commercial products.

As described before, the schematic editor allows building a simple digital networks composed of gates, flip-flops, pre-defined combinational and sequential circuits and custom-defined components (defined as Finite state machine).

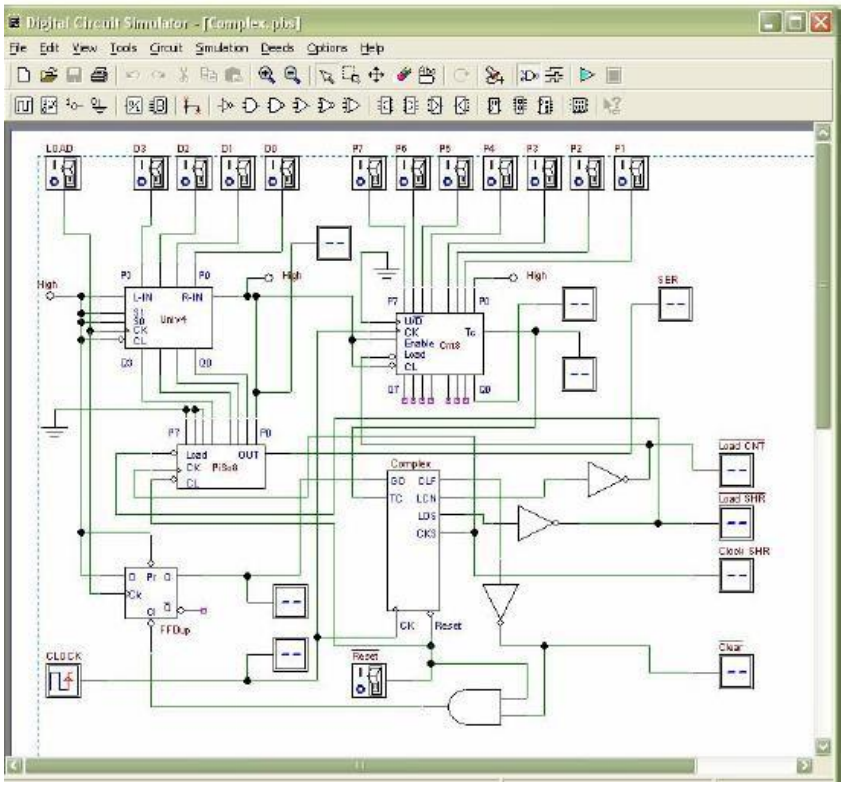

Fig. 1 Circuit Editor of Digital Circuit Simulator (d-DcS)

Simulation can be interactive or in timing-mode. In the first mode, the student can *"animate"* the digital system in the editor, controlling its inputs and observing the results. This is the simplest mode to examine a digital network, and this way of operation can be useful for the beginners. In the timing mode, the behavior of the circuit can be analyzed by a timing diagram window, in which the user can define graphically an input signal sequence and observe the simulation results.

Digital Circuit Simulator (d-DcS): A Simple Example

In following screen shots (Fig. 2a, 2b, and 2c), student can see the circuit during the drawing and then simulated by animation by following this simple steps:

a) student picks-up components from the bin on the Component Tool Bar.

b) connects them using Wires.

c) student activates the animation.

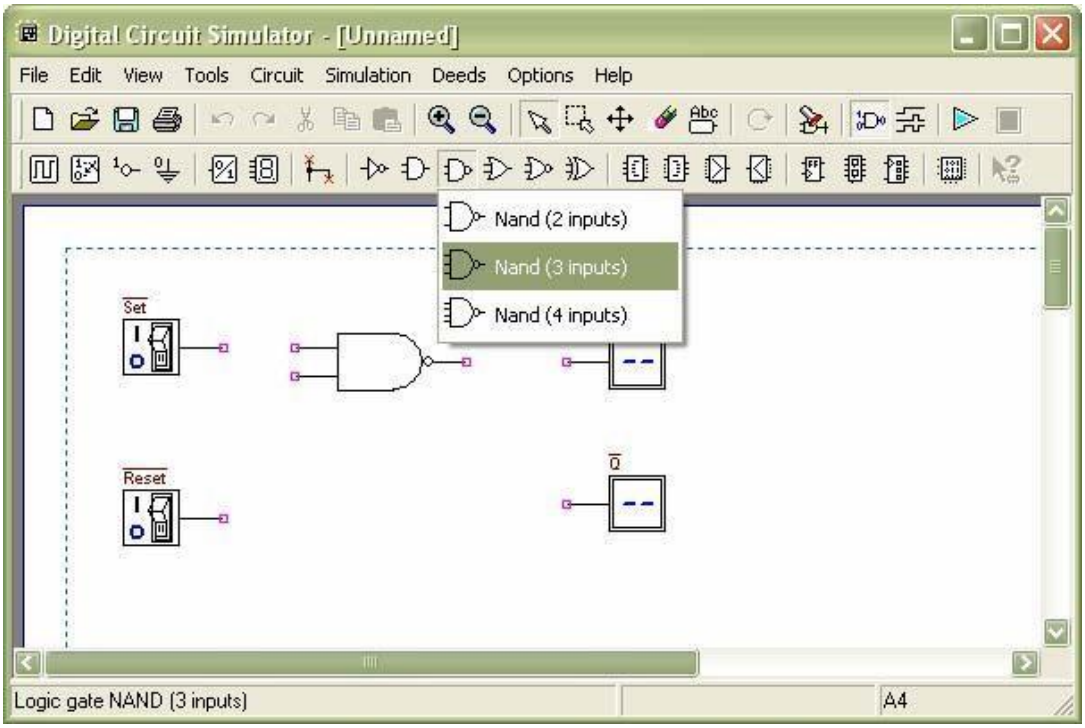

Fig. 2a Drawing Phase of the Digital Circuit Editor: Insertion of Components

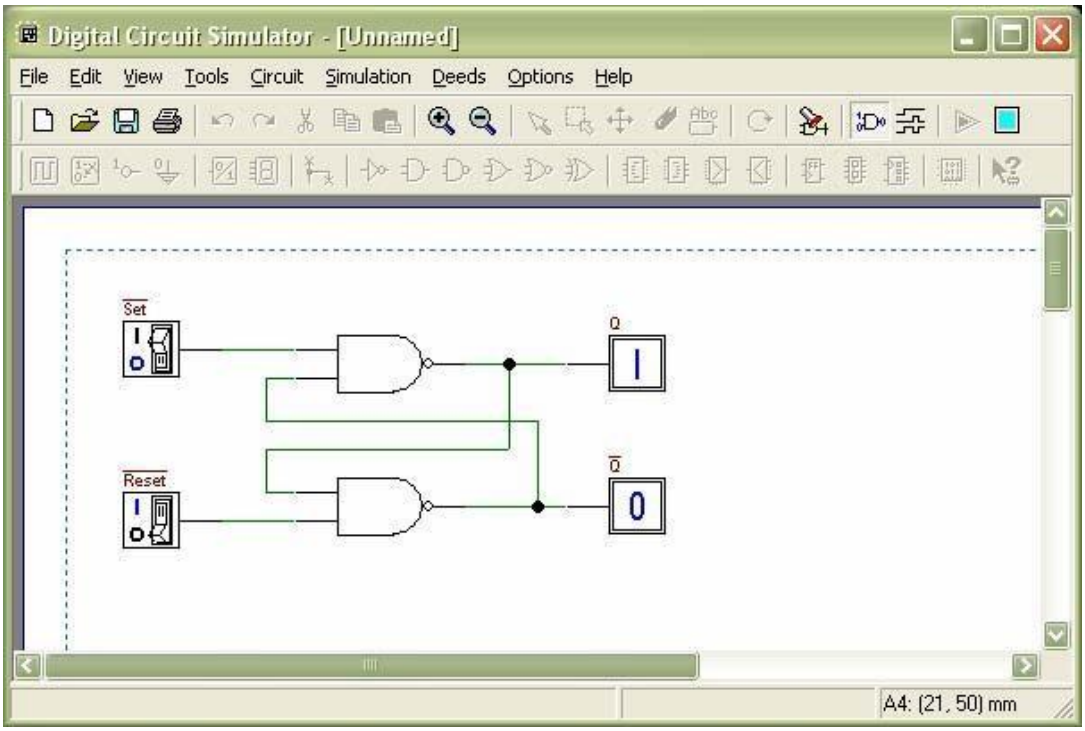

Fig. 2b Next Phase of the Work: Connection of Components using Wires

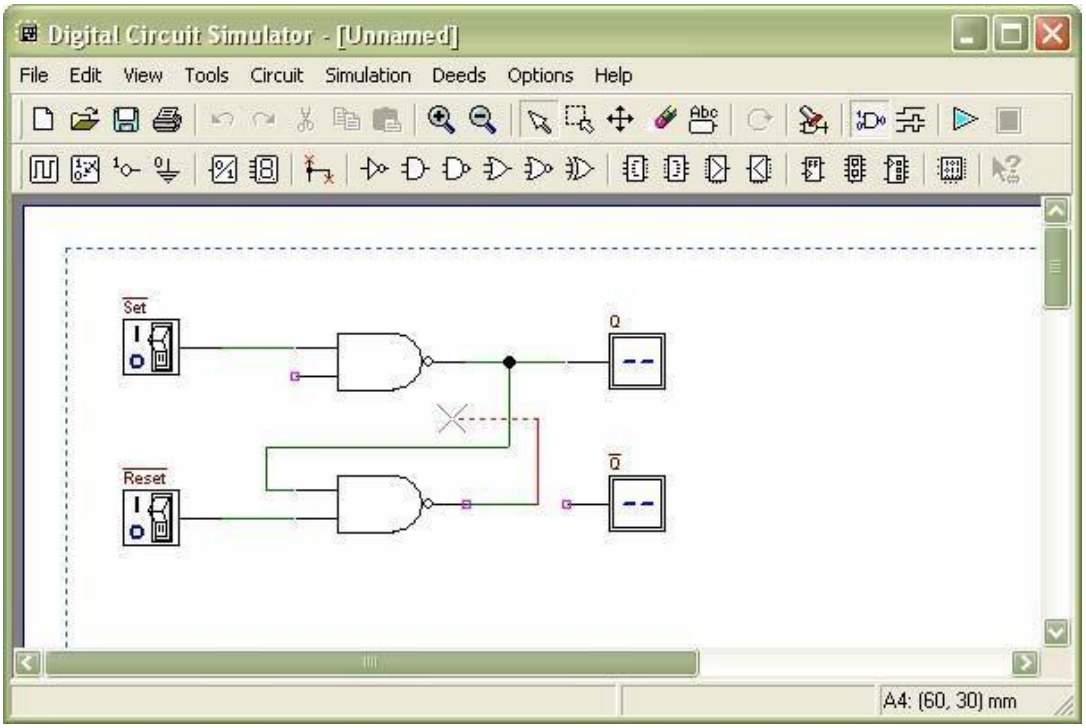

Fig. 2c Animation: User Switches Inputs and the Circuit Shows Changes on Outputs

To exit the 'animation' mode, it is necessary to click on the square 'stop' button.

Instead, if the timing simulation is to be performed, student should click on the Timing Simulation button. This will show the Timing Diagram simulation window (Fig. 3).

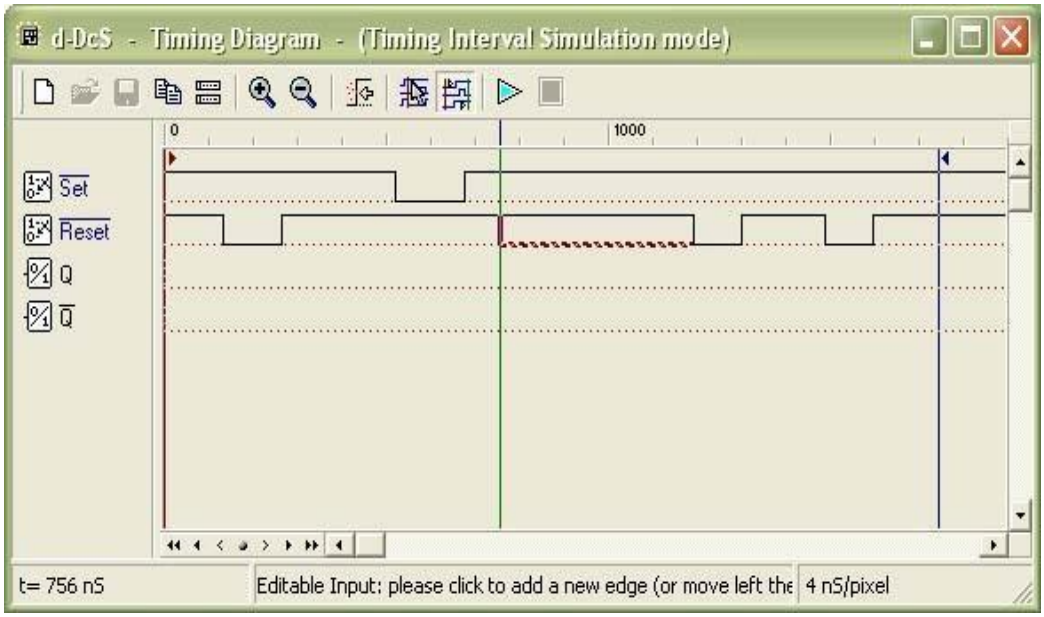

Fig. 3 Timing Diagram Simulation Window

In this window, first student should define the timing of the input signals, drawing them on the diagram with the mouse. A vertical line cursor permits to define the 'end time' of the simulation. When student clicks on the triangular 'play' button on the toolbar, the simulation is executed, and its results are displayed in the same window (Fig. 4).

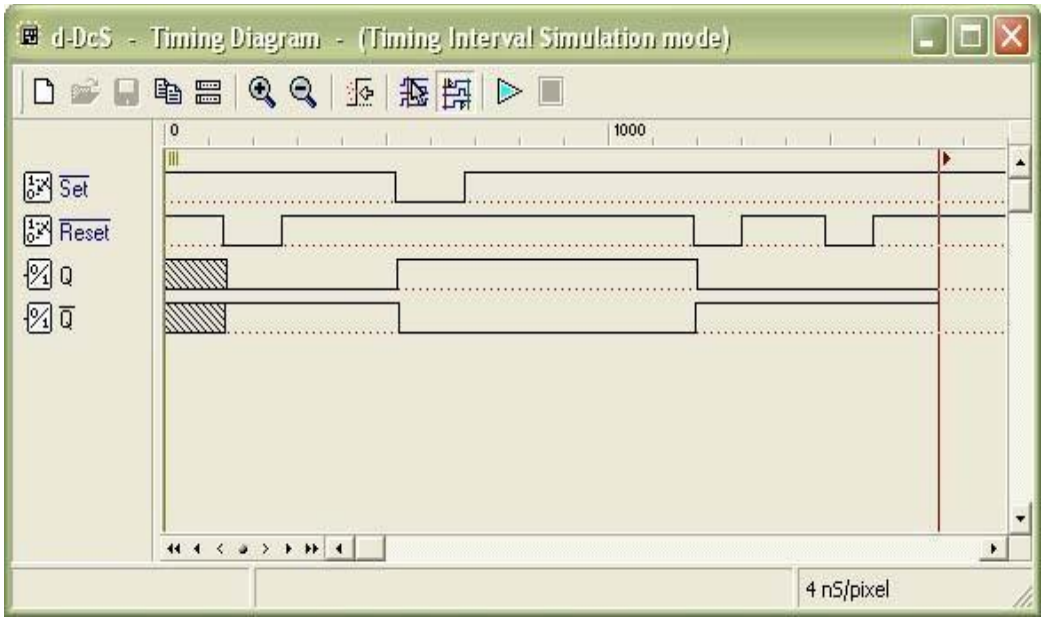

Fig. 4 Timing Simulation Results, Displayed in Timing Diagram Window

Student can verify the correct behavior of the network under test, comparing simulation results with reasoning and theory concepts.

5. Experiment

5.1 Part A:

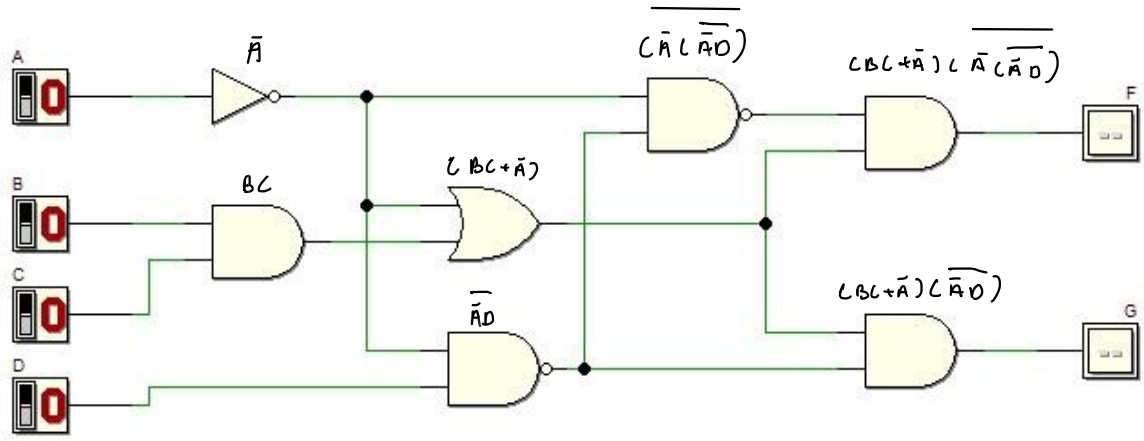

Refer to circuit in Figure 1.

a) Refer to the circuit. Derive Boolean expression for output F and G.

$$F = \overline{(BC+\bar{A})(\bar{A}(\overline{\bar{A}D})}$$

$$G = (BC+\bar{A})(\overline{\bar{A}D})$$

b) Simplify equation output F using laws, rules and De Morgan Theorem, and write the equation in Sum of Product (SOP).

$$F = (BC + \bar{A})\,\overline{(\bar{A}\,\overline{(\bar{A}D)})}$$

$$= (BC + \bar{A})\,(\bar{\bar{A}} + \overline{\overline{(\bar{A}D)}}) \quad \text{de Morgan}$$

$$= (BC + \bar{A})\,(A + (\bar{A}D)) \quad \text{rule 11}$$

$$= (BC + \bar{A})\,(A + D)$$

$$= ABC + BCD + A\bar{A} + \bar{A}D \quad \text{rule 8}$$

$$= ABC + BCD + 0 + \bar{A}D$$

$$= ABC + BCD + \bar{A}D$$

c) Simplify equation output G using laws, rules and De Morgan Theorem, and write the equation in Product of Sum (POS).

$$G = (BC + \bar{A})(\overline{\bar{A}D})$$

$$= (BC + \bar{A})(\bar{\bar{A}} + \bar{D}) \quad \text{de Morgan}$$

$$= (BC + \bar{A})(A + \bar{D}) \quad \text{rule 9}$$

$$= (\bar{A} + B)(\bar{A} + C)(A + \bar{D}) \quad \text{rule 12}$$

c) Simulate the circuit and construct the truth table and complete the following.

Truth table for output circuit F and G shown in Figure 1

Input				Output	
A	B	C	D	F	G
0	0	0	0	0	1
0	0	0	1	1	0
0	0	1	0	0	1
0	0	1	1	1	0
0	1	0	0	0	1
0	1	0	1	1	0
0	1	1	0	0	1
0	1	1	1	1	0
1	0	0	0	0	0
1	0	0	1	0	0
1	0	1	0	0	0
1	0	1	1	0	0
1	1	0	0	0	0
1	1	0	1	0	0
1	1	1	0	1	1
1	1	1	1	1	1

d) Using Deeds, draw circuit in Figure 1. Simulate and complete the waveform output F and G by referring the following diagram:

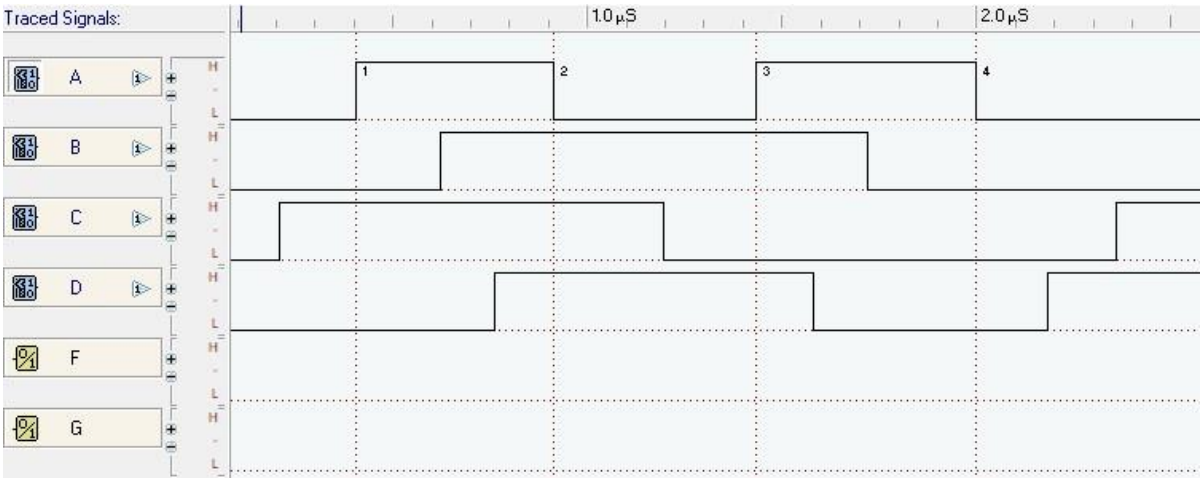

Answer

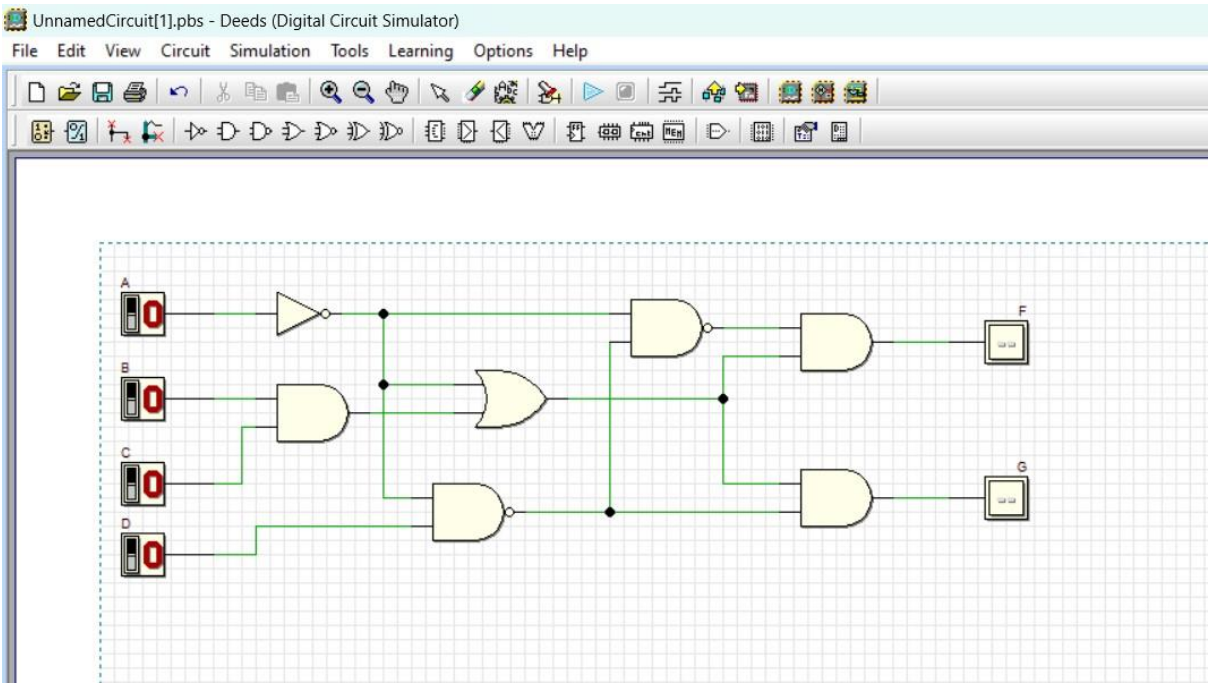

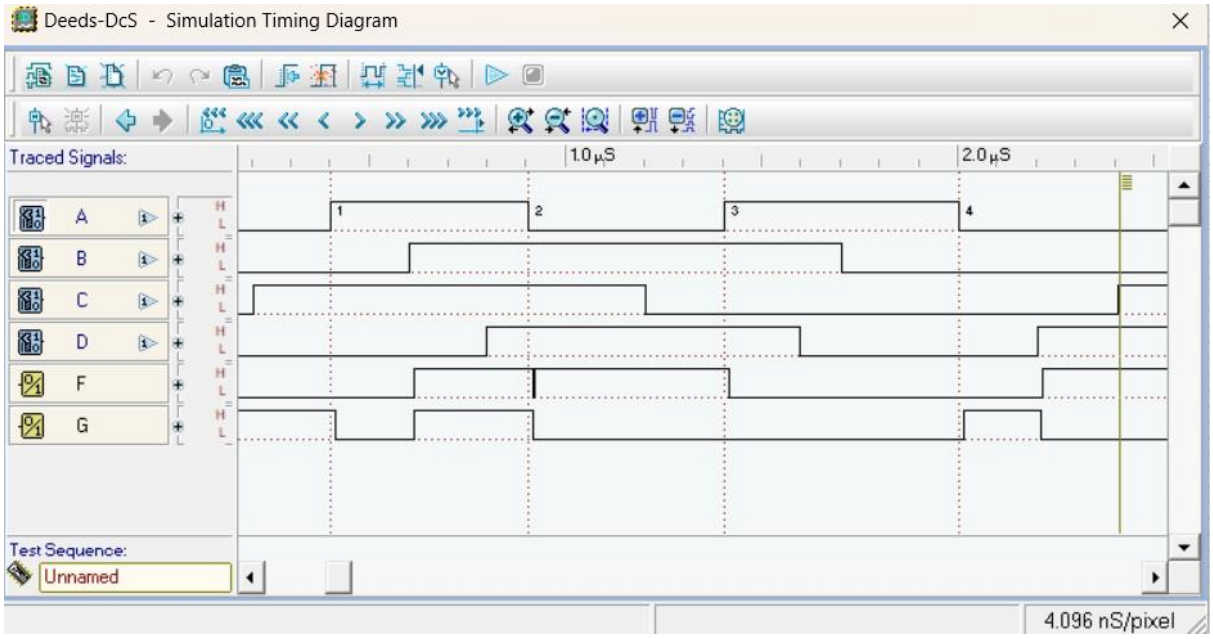
Deeds-DcS - Simulation Timing Diagram
Traced Signals:
1.0 µS
2.0 µS
A
B
C
D
F
G
1
2
3
4
Test Sequence:
Unnamed
4.096 nS/pixel

e) Write Boolean equation for output F using Sigma notation.

$$F = \sum_{ABCD} (1, 3, 5, 7, 14, 15)$$

f) Write Boolean equation for output G using Pi notation.

$$G = \pi_{ABCD} (1, 3, 5, 7, 8, 9, 10, 11, 12, 13)$$

5.2 Part B:

Combinational circuit design process and simulate with Deeds Simulator

Design Process

i) Determine Parameter Input / Output and their relations ii) Construct Truth Table
iii) Using K-Map, get the SOP optimized form of all Boolean equation outputs iv) Draw the circuit and use duality symbol; convert AND-OR circuit to NAND gates ONLY.
v) Simulate the design using Deeds Simulator. Check the results according to Truth Table and Timing Diagram Operation.

Problem Situation

Using universal gate **NAND gates** only, design a logic circuit that controls an LRT coach door *OPEN* operation at 3 LRT Stations: *Pandan (S1), Pudu (S2)* and *Maluri (S3)*.

Consider the following **inputs**: ○

LRT coach moving status (S)

- *S = bit 1 indicates the coach has stopped.*
- *S = bit 0 indicates the coach is moving.*

○ *Sensor location at Station S1, S2, and S3*

- *HIGH indicates the LRT coach has arrived at the particular station. For instance, S1 = 1 indicates LRT coach has arrived at station S1, and sensor S2=S3=0.*
- *It is IMPOSSIBLE for the LRT coach to arrive at more than one station at one time.*

The circuit **outputs** are the *OPEN* and *ALARM* signal ○

OPEN = bit 1 indicates the coach door will be opened ○ *ALARM =bit 1 indicates the alarm is activated*

The following are the **conditions** for *OPEN* and *ALARM* outputs at Station *S1*, *S2*, and *S3* ○

The door will be opened ONLY IF the coach stopped at any ONE of the stations.

○ *The alarm will be activated:*

- *If the coach arrives at any station and it does not stop.* ***or*** ▪ *If the coach stopped but NOT at stations S1, S2 or S3.*

Experimental steps

i) Construct Truth Table in Table 1 for the LRT operations. Use variables *S, S1, S2,* and *S3* as INPUTS and *OPEN* and *ALARM* as OUTPUTS.

Table 1

INPUT				**OUTPUT**	
S	**S1**	**S2**	**S3**	**OPEN**	**ALARM**
0	0	0	0	0	0
0	0	0	1	0	1
0	0	1	0	0	1
0	0	1	1	x	x
0	1	0	0	0	1
0	1	0	1	x	0
0	1	1	0	X	x
0	1	1	1	x	X
1	0	0	0	0	1
1	0	0	1	1	0
1	0	1	0	1	0
1	0	1	1	X	x
1	1	0	0	1	0
1	1	0	1	x	X
1	1	1	0	X	x
1	1	1	1	x	x

ii)

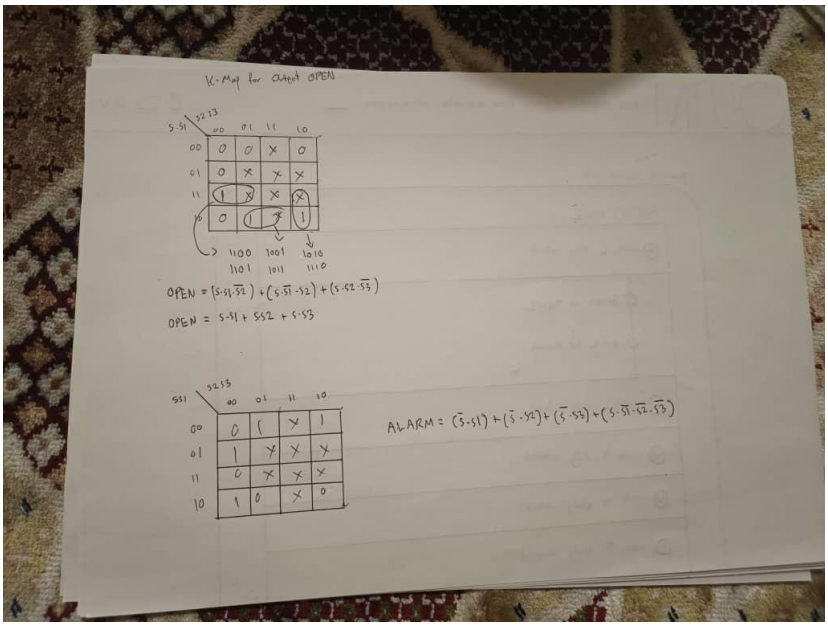

Use K-Map to get optimized SOP Boolean equations for the *OPEN* and *ALARM* circuits.

iii)

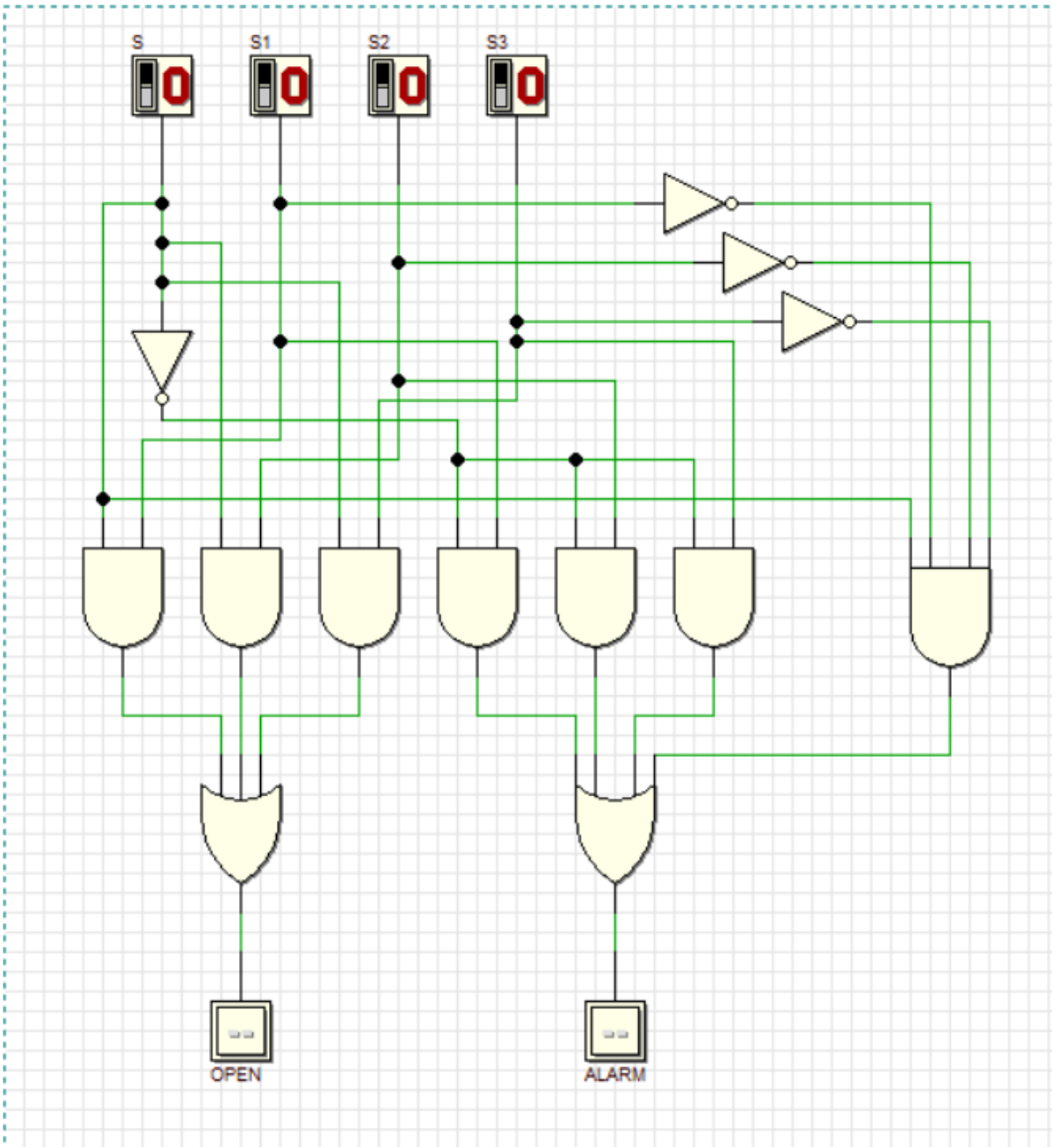

From equations in (ii), draw your final *OPEN* and *ALARM* circuits using Deeds Simulator.

iv) Simulate the circuit design in (iii) and construct Truth Table in Table 2.

Table 2

INPUT				OUTPUT	
S	**S1**	**S2**	**S3**	**OPEN**	**ALARM**
0	0	0	0	0	0
0	0	0	1	0	1
0	0	1	0	0	1
0	0	1	1	0	1
0	1	0	0	0	1
0	1	0	1	0	1
0	1	1	0	0	1
0	1	1	1	0	1
1	0	0	0	0	1
1	0	0	1	1	0
1	0	1	0	1	0
1	0	1	1	1	0
1	1	0	0	1	0
1	1	0	1	1	0
1	1	1	0	1	0
1	1	1	1	1	0

Compare the answer of Table 2 and Table 1. What is your conclusion?

Output in Table 1 is less than Table 2. This is because table 1 includes the don't care value and haven't been simplified yet, while table 2 don't have don't care and have been simplified.

v)

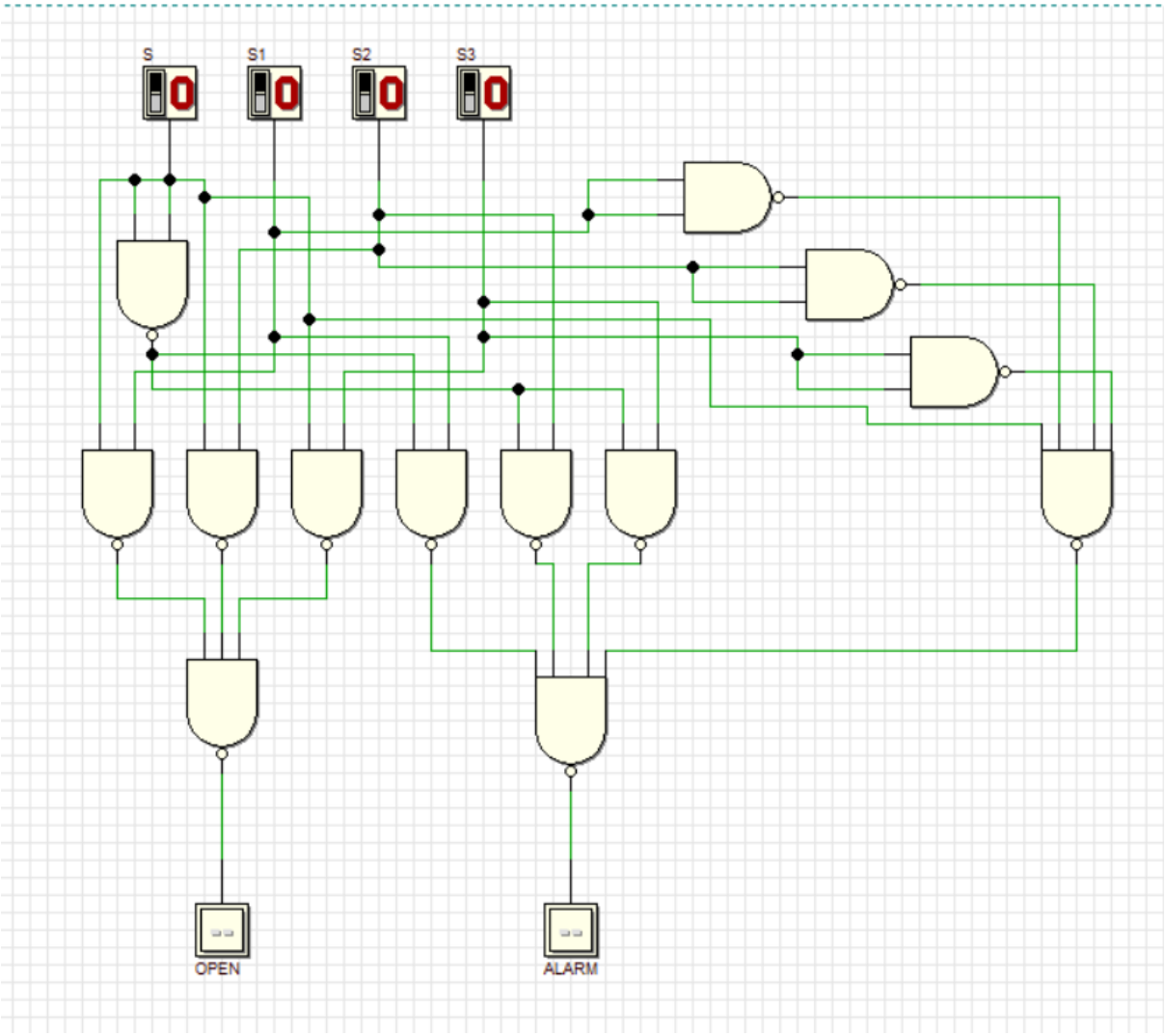

Use dual symbol to convert, AND-OR circuit to NAND gates only. Draw the final circuit using Deeds Simulator.

vi) Simulate the final NAND gates design in (v) and construct Truth Table in Table 3.

Table 3

INPUT				OUTPUT	
S	**S1**	**S2**	**S3**	**OPEN**	**ALARM**
0	0	0	0	0	0
0	0	0	1	0	1
0	0	1	0	0	1
0	0	1	1	0	1
0	1	0	0	0	1
0	1	0	1	0	1
0	1	1	0	0	1
0	1	1	1	0	1
1	0	0	0	0	1
1	0	0	1	1	0
1	0	1	0	1	0
1	0	1	1	1	0
1	1	0	0	1	0
1	1	0	1	1	0
1	1	1	0	1	0
1	1	1	1	1	0

Compare the answer of Table 2 and Table 3. What is your conclusion?

Table 2 and table 3 both have the same output because both of them use the same expression and don't include don't care case. It just convert it to NAND Gates only.

Fully Completed ☐ Partially Completed ☐ Completed Checked by: _____