Combined Graduate Level Examination 2024 Tier I

Roll Number	3013007239
Candidate Name	AMAN SINGH
Venue Name	ARYA MAHILA PG COLLEGE
Exam Date	09/09/2024
Exam Time	4:00 PM - 5:00 PM
Subject	Combined Graduate Level Examination Tier I

Section : **General Intelligence and Reasoning**

Q.1 Three of the following numbers are alike in a certain way and one is different. Pick the odd one out.
(NOTE : Operations should be performed on the whole numbers, without breaking down the numbers into its constituent digits. E.g. 13 – Operations on 13 such as adding /deleting /multiplying etc., to 13 can be performed. Breaking down 13 into 1 and 3 and then performing mathematical operations on 1 and 3 is not allowed.)

Ans
✗ 1. 36 – 84
✗ 2. 66 – 154
✓ 3. 33 – 72
✗ 4. 72 – 168

Question ID :**630680389588**
Option 1 ID :**6306801518810**
Option 2 ID :**6306801518811**
Option 3 ID :**6306801518812**
Option 4 ID :**6306801518813**
Status :**Answered**
Chosen Option :**3**

Q.2 Select the option that is related to the fifth letter-cluster in the same way as the second letter-cluster is related to the first letter-cluster and the fourth letter-cluster is related to the third letter-cluster.
CWE:ZFX ::PYT:MDI :: KIL:?

Ans
✗ 1. PRO
✗ 2. PQO
✓ 3. RTQ
✗ 4. STQ

Question ID :**630680416748**
Option 1 ID :**6306801625755**
Option 2 ID :**6306801625758**
Option 3 ID :**6306801625756**
Option 4 ID :**6306801625757**
Status :**Answered**
Chosen Option :**3**

Q.3

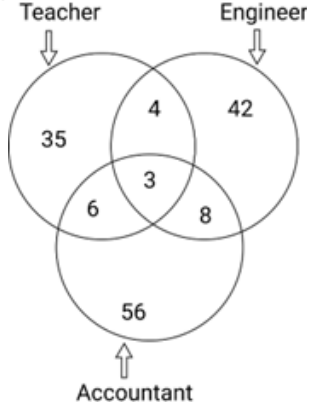

Study the given diagram carefully and answer the question that follows. The numbers in different sections indicate the number of persons who have applied for different posts.

What is the total number of persons who have applied for more than one post?

Ans
✔ 1. 21
✘ 2. 113
✘ 3. 15
✘ 4. 18

Question ID :**630680195790**
Option 1 ID :**630680759613**
Option 2 ID :**630680759611**
Option 3 ID :**630680759614**
Option 4 ID :**630680759612**
Status :**Answered**
Chosen Option :**1**

Q.4

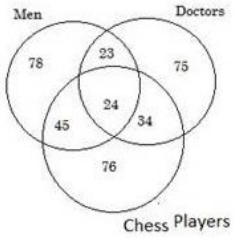

The following Venn diagram shows Men's profession as Doctors and Chess Players.

How many men are doctors?

Ans
1. 24
✔ 2. 47
3. 23
4. 34

Question ID :**63068082920**
Option 1 ID :**630680321541**
Option 2 ID :**630680321540**
Option 3 ID :**630680321542**
Option 4 ID :**630680321543**
Status :**Answered**
Chosen Option :**2**

Q.5 Which of the following terms will replace the question mark (?) in the given series?
MFT, NIS, PLQ, SON, WRJ, ?

Ans
✗ 1. BVD
✗ 2. RUE
✓ 3. BUE
✗ 4. BUP

Question ID :**630680417049**
Option 1 ID :**6306801626960**
Option 2 ID :**6306801626959**
Option 3 ID :**6306801626961**
Option 4 ID :**6306801626962**
Status :**Answered**
Chosen Option :**3**

Q.6 In a certain code language,
A + B means 'A is the son of B',
A − B means 'A is the sister of B',
A × B means 'A is the brother of B' and
A ÷ B means 'A is the mother of B'.
Based on the above, how is T related to P if 'P ÷ Q × R − M + T'?

Ans
✗ 1. Father
✗ 2. Son
✓ 3. Husband
✗ 4. Brother

Question ID :**630680284899**
Option 1 ID :**6306801107595**
Option 2 ID :**6306801107598**
Option 3 ID :**6306801107596**
Option 4 ID :**6306801107597**
Status :**Answered**
Chosen Option :**3**

Q.7 What will come in place of the question mark (?) in the following equation, if '+' and '–' are interchanged and '×' and '÷' are interchanged?
321 – 371 ÷ 22 + 216 × 6 = ?

Ans
✗ 1. 7884
✓ 2. 8447
✗ 3. 7848
✗ 4. 8747

Question ID :**630680411716**
Option 1 ID :**6306801605700**
Option 2 ID :**6306801605699**
Option 3 ID :**6306801605702**
Option 4 ID :**6306801605701**
Status :**Answered**
Chosen Option :**2**

Q.8 Select the set in which the numbers are related in the same way as are the numbers of the following sets.
(NOTE: Operations should be performed on the whole numbers, without breaking down the numbers into its constituent digits. E.g. 13 – Operations on 13 such as adding /deleting /multiplying etc. to 13 can be performed. Breaking down 13 into 1 and 3 and then performing mathematical operations on 1 and 3 is not allowed.)
(19, 456, 6)
(16, 320, 5)

Ans
✗ 1. (14, 210, 5)
✗ 2. (18, 378, 7)
✓ 3. (18, 648, 9)
✗ 4. (21, 504, 8)

Question ID :**630680336439**
Option 1 ID :**6306801308478**
Option 2 ID :**6306801308477**
Option 3 ID :**6306801308479**
Option 4 ID :**6306801308480**
Status :**Answered**
Chosen Option :**3**

Q.9

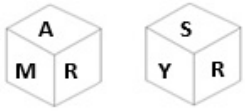

Six letters A, M, R, S, Y and Q are written on different faces of a dice. Two positions of this dice are shown in the figures below. Find the letter on the face opposite to S.

Ans
✗ 1. Y
✗ 2. M
✗ 3. Q
✓ 4. A

Question ID :**630680222374**
Option 1 ID :**630680863330**
Option 2 ID :**630680863329**
Option 3 ID :**630680863327**
Option 4 ID :**630680863328**
Status :**Answered**
Chosen Option :**4**

Q.10

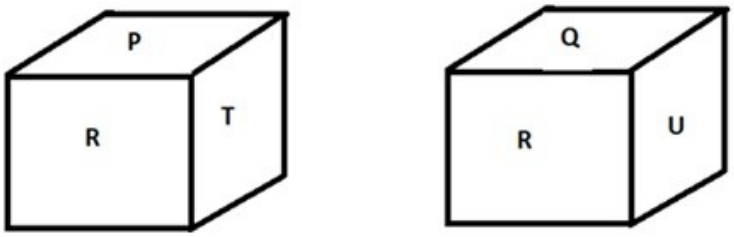

Six letters P, Q, R, S, T and U are written on different faces of a dice. Two positions of this dice are shown in the figure below. Find the letter on the face opposite to R.

Ans

✔ 1. S

✘ 2. Q

✘ 3. T

✘ 4. U

Question ID :**630680189141**
Option 1 ID :**630680733374**
Option 2 ID :**630680733373**
Option 3 ID :**630680733376**
Option 4 ID :**630680733375**
Status :**Answered**
Chosen Option :**1**

Q.11

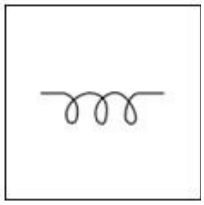

Select the option figure in which the given figure (X) is embedded (rotation is NOT allowed).

(X)

Ans

✔ 1.

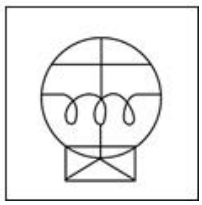

✘ 2.

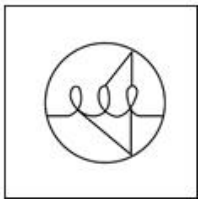

✘ 3.

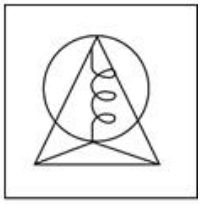

✘ 4.

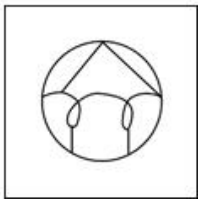

Question ID :**630680296891**
Option 1 ID :**6306801155208**
Option 2 ID :**6306801155210**
Option 3 ID :**6306801155207**
Option 4 ID :**6306801155209**
Status :**Answered**
Chosen Option :**1**

Q.12 Select the set in which the numbers are related in the same way as are the numbers of the following sets.
(34, 47, 62)
(119, 142, 167)
(NOTE: Operations should be performed on the whole numbers, without breaking down the numbers into its constituent digits. E.g. 13 – Operations on 13 such as adding /deleting /multiplying etc. to 13 can be performed. Breaking down 13 into 1 and 3 and then performing mathematical operations on 1 and 3 is not allowed)

Ans
✗ 1. (64, 78, 99)
✗ 2. (27, 38, 51)
✓ 3. (79, 98, 119)
✗ 4. (48, 65, 82)

Question ID :**630680329240**
Option 1 ID :**6306801280784**
Option 2 ID :**6306801280781**
Option 3 ID :**6306801280783**
Option 4 ID :**6306801280782**
Status :**Answered**
Chosen Option :**3**

Q.13 Which of the four options will replace the question mark (?) in the following series?
XF 11 , YI 15, ZL 19 , AO 23, ?

Ans
✓ 1. BR 27
✗ 2. BP 26
✗ 3. CQ 25
✗ 4. CR 25

Question ID :**630680416330**
Option 1 ID :**6306801624086**
Option 2 ID :**6306801624084**
Option 3 ID :**6306801624085**
Option 4 ID :**6306801624083**
Status :**Answered**
Chosen Option :**1**

Q.14

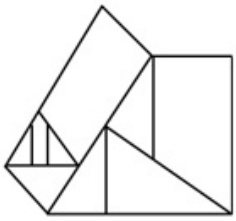

How many triangles are there in the given figure?

Ans
✗ 1. 6
✓ 2. 8
✗ 3. 4
✗ 4. 5

Question ID :**630680296585**
Option 1 ID :**6306801153993**
Option 2 ID :**6306801153994**
Option 3 ID :**6306801153991**
Option 4 ID :**6306801153992**
Status :**Answered**
Chosen Option :**2**

Q.15 In the following number-pairs, the second number is obtained by applying certain mathematical operations to the first number. Select the set in which the numbers are related in the same way as are the numbers of the following sets.
(NOTE : Operations should be performed on the whole numbers, without breaking down the numbers into its constituent digits. E.g. 13 – Operations on 13 such as adding /deleting /multiplying etc., to 13 can be performed. Breaking down 13 into 1 and 3 and then performing mathematical operations on 1 and 3 is not allowed.)
(12, 145)
(9, 82)

Ans
✗ 1. (8, 69)
✗ 2. (16, 256)
✗ 3. (22, 483)
✓ 4. (14, 197)

Question ID :**630680338906**
Option 1 ID :**6306801318216**
Option 2 ID :**6306801318213**
Option 3 ID :**6306801318214**
Option 4 ID :**6306801318215**
Status :**Answered**
Chosen Option :**4**

Q.16 In a certain code language, 'SET' is coded as '37' and 'MIX' is coded as '35'. How will 'WAR' be coded in that language?

Ans
✗ 1. 21
✗ 2. 29
✗ 3. 32
✓ 4. 39

Question ID :**630680285529**
Option 1 ID :**6306801110086**
Option 2 ID :**6306801110084**
Option 3 ID :**6306801110085**
Option 4 ID :**6306801110083**
Status :**Not Answered**
Chosen Option :**--**

Q.17 Which two numbers (not digits) should be interchanged to make the given equation correct?
24 ÷ 3 – 4 × 2 + 6 × 5 +12 = 50

Ans
✗ 1. 4 and 3
✗ 2. 5 and 4
✗ 3. 3 and 2
✓ 4. 24 and 12

Question ID :**630680319378**
Option 1 ID :**6306801242420**
Option 2 ID :**6306801242419**
Option 3 ID :**6306801242418**
Option 4 ID :**6306801242417**
Status :**Answered**
Chosen Option :**4**

Q.18 The position of how many letters will remain unchanged if each of the letter in the word 'JANITOR' is arranged in English alphabetical order?

Ans
✗ 1. Three
✗ 2. Two
✓ 3. Zero
✗ 4. One

Question ID :**630680349932**
Option 1 ID :**6306801362017**
Option 2 ID :**6306801362020**
Option 3 ID :**6306801362019**
Option 4 ID :**6306801362018**
Status :**Answered**
Chosen Option :**3**

Q.19 Select the combination of letters that when sequentially placed in the blanks of the given series will complete the series.
P _ A A _ _ Z A _V _ _ A _ _

Ans
✓ 1. ZVPAPZAV
✗ 2. VZAAPVPZ
✗ 3. VPZZPVAP
✗ 4. ZPVVAPVZ

Question ID :**630680296794**
Option 1 ID :**6306801154826**
Option 2 ID :**6306801154824**
Option 3 ID :**6306801154825**
Option 4 ID :**6306801154823**
Status :**Answered**
Chosen Option :**1**

Q.20

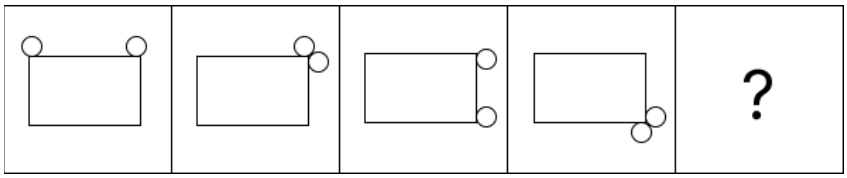

Identify the figure given in the options which when put in place of the question mark (?) will logically complete the series?

Ans

✔ 1.
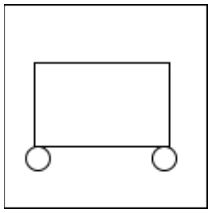

✘ 2.
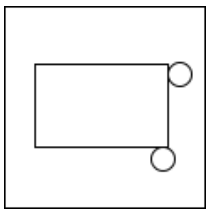

✘ 3.
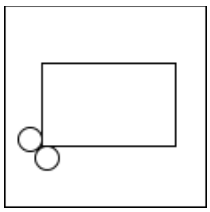

✘ 4.
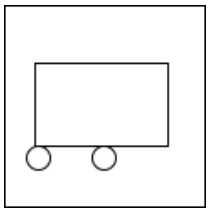

Question ID :**630680471501**
Option 1 ID :**6306801841719**
Option 2 ID :**6306801841720**
Option 3 ID :**6306801841718**
Option 4 ID :**6306801841721**
Status :**Answered**
Chosen Option :**1**

Q.21

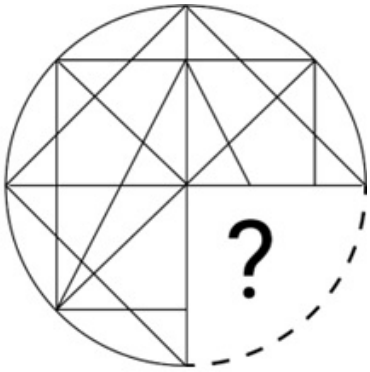

Select the option that will replace the question mark (?) in the figure given below to complete the pattern.

Ans

✗ 1.

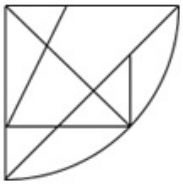

✗ 2.

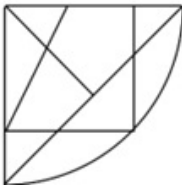

✗ 3.

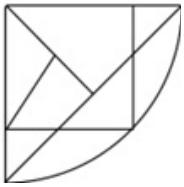

✓ 4.

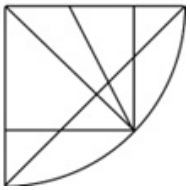

Question ID :**630680313771**
Option 1 ID :**6306801220925**
Option 2 ID :**6306801220927**
Option 3 ID :**6306801220928**
Option 4 ID :**6306801220926**
Status :**Answered**
Chosen Option :**4**

Q.22 Select the number from the given options to complete the series.
35, 38, 43, 50, 59,

Ans
✗ 1. 62
✗ 2. 68
✗ 3. 78
✓ 4. 70

Question ID :**630680411912**
Option 1 ID :**6306801606483**
Option 2 ID :**6306801606486**
Option 3 ID :**6306801606484**
Option 4 ID :**6306801606485**
Status :**Answered**
Chosen Option :**4**

Q.23 Four letter-clusters have been given, out of which three are alike in some manner and one is different. Select the letter-cluster that is different.
Note: The odd one out is not based on the number of consonants/vowels or their position in the letter cluster.

Ans
✗ 1. PSUV
✗ 2. TWYZ
✗ 3. FIKL
✓ 4. BEHI

Question ID :**63068085565**
Option 1 ID :**630680331767**
Option 2 ID :**630680331765**
Option 3 ID :**630680331764**
Option 4 ID :**630680331766**
Status :**Answered**
Chosen Option :**4**

Q.24 In a certain code language, 'SILK' is written as 'TIML' and 'INSECT' is written as 'IOTEDU'. How will 'CHANGE' be written in that language?

Ans
✓ 1. DIAOHE
✗ 2. DEIHAO
✗ 3. DEIOHA
✗ 4. DOIHAE

Question ID :**630680416129**
Option 1 ID :**6306801623280**
Option 2 ID :**6306801623281**
Option 3 ID :**6306801623282**
Option 4 ID :**6306801623279**
Status :**Answered**
Chosen Option :**1**

Q.25

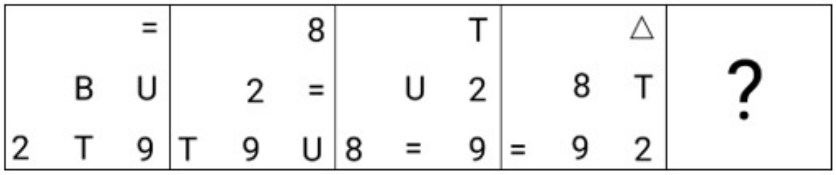

Which figure should replace the question mark (?) if the following series were to be continued?

Ans

✔ 1.
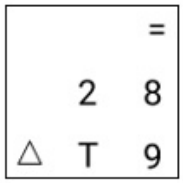

✘ 2.
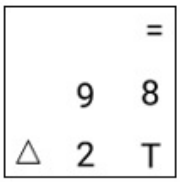

✘ 3.
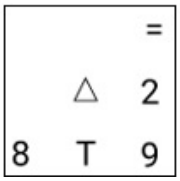

✘ 4.
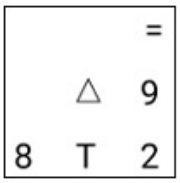

Question ID :**630680214428**
Option 1 ID :**630680831746**
Option 2 ID :**630680831744**
Option 3 ID :**630680831743**
Option 4 ID :**630680831745**
Status :**Answered**
Chosen Option :**1**

Section : **General Awareness**

Q.1 Under which of the following Acts was the power to rule India, transferred from the English East India Company to the British Crown?

Ans
✘ 1. Charter Act of 1833
✘ 2. Regulating Act 1773
✔ 3. Government of India Act 1858
✘ 4. Pitt's India Act 1784

Question ID :**630680412329**
Option 1 ID :**6306801608139**
Option 2 ID :**6306801608142**
Option 3 ID :**6306801608141**
Option 4 ID :**6306801608140**
Status :**Answered**
Chosen Option :**3**

Q.2 Which of the following is a straight-chain alkyl carboxylic acid with the chemical formula $CH_3CH_2CH_2CO_2H$?

Ans
✗ 1. Propionic acid
✗ 2. Ethanoic acid
✗ 3. Methanoic acid
✓ 4. Butyric acid

Question ID :**63068085789**
Option 1 ID :**630680332616**
Option 2 ID :**630680332619**
Option 3 ID :**630680332618**
Option 4 ID :**630680332617**
Status :**Answered**
Chosen Option :**4**

Q.3 Which of the following Illustrations shows the mitochondrion's structural details?

a
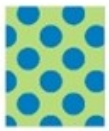
b
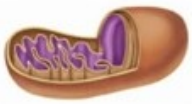
c
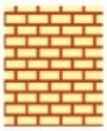
d
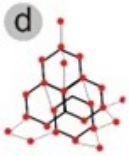

Ans
✓ 1. b
✗ 2. c
✗ 3. d
✗ 4. a

Question ID :**630680305624**
Option 1 ID :**6306801188870**
Option 2 ID :**6306801188871**
Option 3 ID :**6306801188872**
Option 4 ID :**6306801188869**
Status :**Answered**
Chosen Option :**1**

Q.4 In Pradhan Mantri Gramin Awaas yojana, the cost of unit assistance is shared between Central and State Governments in the ratio_____in plain areas.

Ans
✗ 1. 40 : 60
✓ 2. 60 : 40
✗ 3. 90 : 10
✗ 4. 30 : 70

Question ID :**630680339469**
Option 1 ID :**6306801320447**
Option 2 ID :**6306801320446**
Option 3 ID :**6306801320445**
Option 4 ID :**6306801320448**
Status :**Not Answered**
Chosen Option :**--**

Q.5 In which year was the 'Naye Bharat Ke Sapne' campaign launched by Meta and the Ministry of Women?

Ans
✗ 1. 2021
✗ 2. 2020
✓ 3. 2023
✗ 4. 2022

Question ID :**630680413085**
Option 1 ID :**6306801611164**
Option 2 ID :**6306801611163**
Option 3 ID :**6306801611166**
Option 4 ID :**6306801611165**
Status :**Not Answered**
Chosen Option :**--**

Q.6 Which of the following statements is INCORRECT?

Ans
✗ 1. Antioxidants are added to foods containing fats and oil to prevent oxidation.
✓ 2. Fats and oils get reduced over time and smell bad.
✗ 3. Fats and oils are oxidised, they become rancid.
✗ 4. Chips manufacturers usually flush bags of chips with Nitrogen to prevent the chips from getting ranicid.

Question ID :**630680517157**
Option 1 ID :**6306802021026**
Option 2 ID :**6306802021025**
Option 3 ID :**6306802021024**
Option 4 ID :**6306802021027**
Status :**Answered**
Chosen Option :**2**

Q.7 Who among the following devised the system of 'Subsidiary Alliance'?

Ans
✗ 1. Lord Dalhousie
✗ 2. Lord William Bentinck
✓ 3. Lord Wellesley
✗ 4. Lord Canning

Question ID :**630680511530**
Option 1 ID :**6306801999242**
Option 2 ID :**6306801999245**
Option 3 ID :**6306801999244**
Option 4 ID :**6306801999243**
Status :**Not Answered**
Chosen Option :**--**

Q.8 Article 77 of the Indian Constitution deals with the_____.

Ans
✗ 1. term of office of the Vice-President
✓ 2. conduct of business of the Government of India
✗ 3. oath of office by the Vice-President
✗ 4. Vice-President of India

Question ID :**630680326513**
Option 1 ID :**6306801270139**
Option 2 ID :**6306801270137**
Option 3 ID :**6306801270140**
Option 4 ID :**6306801270138**
Status :**Answered**
Chosen Option :**2**

Q.9 At which Olympics was Kho-Kho featured in an exhibition in the main stadium?

Ans
✗ 1. 2008
✗ 2. 2016
✓ 3. 1936
✗ 4. 1932

Question ID :**630680510752**
Option 1 ID :**6306801996138**
Option 2 ID :**6306801996141**
Option 3 ID :**6306801996140**
Option 4 ID :**6306801996139**
Status :**Answered**
Chosen Option :**2**

Q.10 'Nuakhai' is the state festival of:

Ans
✗ 1. Bihar
✗ 2. Meghalaya
✗ 3. Tamil Nadu
✓ 4. Odisha

Question ID :**630680216004**
Option 1 ID :**630680837992**
Option 2 ID :**630680837994**
Option 3 ID :**630680837993**
Option 4 ID :**630680837991**
Status :**Not Answered**
Chosen Option :**--**

Q.11 Which of the following statements is correct?.

Ans
✗ 1. The five-year plan always focused on the growth of the tertiary sector.
✓ 2. The five-year plan permits long-term intervention by the government in the economy.
✗ 3. The five-year plan focuses mostly on private intervention in the economy.
✗ 4. A five-year plan always stresses market-oriented activities.

Question ID :**630680410440**
Option 1 ID :**6306801600478**
Option 2 ID :**6306801600476**
Option 3 ID :**6306801600477**
Option 4 ID :**6306801600479**
Status :**Answered**
Chosen Option :**2**

Q.12 What is the length of Indian Railways network, according to Railway Yearbook 2019-20?

Ans
✗ 1. 2,402 km
✗ 2. 63,950 km
✗ 3. 1,604 km
✓ 4. 67,956 km

Question ID :**630680209064**
Option 1 ID :**630680810473**
Option 2 ID :**630680810471**
Option 3 ID :**630680810472**
Option 4 ID :**630680810474**
Status :**Not Answered**
Chosen Option :**--**

Q.13 Which of the following countries won the first men's Asian Hockey Championship trophy?

Ans
✗ 1. Japan
✓ 2. India
✗ 3. Pakistan
✗ 4. China

Question ID :**630680510809**
Option 1 ID :**6306801996368**
Option 2 ID :**6306801996367**
Option 3 ID :**6306801996369**
Option 4 ID :**6306801996366**
Status :**Answered**
Chosen Option :**2**

Q.14 Which of the following is the largest crustal plate on Earth with an area of over 103,000,000 km^2?

Ans
✗ 1. Eurasian plate
✓ 2. Pacific plate
✗ 3. South American plate
✗ 4. African plate

Question ID :**630680302922**
Option 1 ID :**6306801178352**
Option 2 ID :**6306801178350**
Option 3 ID :**6306801178351**
Option 4 ID :**6306801178353**
Status :**Answered**
Chosen Option :**4**

Q.15 Hot local wind that flows over north India in summer is known as:

Ans
✗ 1. Purga
✓ 2. Loo
✗ 3. Mango showers
✗ 4. Chinook

Question ID :**630680302660**
Option 1 ID :**6306801177309**
Option 2 ID :**6306801177308**
Option 3 ID :**6306801177306**
Option 4 ID :**6306801177307**
Status :**Answered**
Chosen Option :**2**

Q.16 Silappathikaram (the Jewelled Anklet), the earliest epic poem in Tamil was written in the 5th - 6th Century CE by_____.

Ans
✓ 1. Ilango Adigal
✗ 2. Sittalai Sattanar
✗ 3. Tirumalisai Alwar
✗ 4. Tolkappiyar

Question ID :**630680412467**
Option 1 ID :**6306801608693**
Option 2 ID :**6306801608691**
Option 3 ID :**6306801608694**
Option 4 ID :**6306801608692**
Status :**Not Answered**
Chosen Option :**--**

Q.17 Which Article of the Indian Constitution prohibits providing of any religious instruction in the educational institutions maintained by the State?

Ans
✔ 1. Article 28
✘ 2. Article 30
✘ 3. Article 29
✘ 4. Article 31

Question ID :**630680305529**
Option 1 ID :**6306801188489**
Option 2 ID :**6306801188491**
Option 3 ID :**6306801188490**
Option 4 ID :**6306801188492**
Status :**Not Answered**
Chosen Option :**--**

Q.18 Who among the following was the youngest instrumentalist to be awarded the Padma Bhushan, the third highest civilian award of India in 2002?

Ans
✘ 1. Pandit Bhimsen Joshi
✘ 2. Ustad Bismillah Khan
✘ 3. Pandit Ravi Shankar
✔ 4. Ustad Zakir Hussain

Question ID :**6306801048036**
Option 1 ID :**6306804114190**
Option 2 ID :**6306804114193**
Option 3 ID :**6306804114192**
Option 4 ID :**6306804114191**
Status :**Not Answered**
Chosen Option :**--**

Q.19 Which of the following is an inactivated (killed) polio vaccine developed in 1952?

Ans
✔ 1. Salk vaccine
✘ 2. HDCV vaccine
✘ 3. TAB vaccine
✘ 4. Imvanex vaccine

Question ID :**630680407430**
Option 1 ID :**6306801588659**
Option 2 ID :**6306801588661**
Option 3 ID :**6306801588658**
Option 4 ID :**6306801588660**
Status :**Not Answered**
Chosen Option :**--**

Q.20 In which of the following states is the Nrityagram, an Odissi dance institution, located?

Ans
✔ 1. Karnataka
✘ 2. Maharashtra
✘ 3. Tamil Nadu
✘ 4. Kerala

Question ID :**630680216215**
Option 1 ID :**630680838835**
Option 2 ID :**630680838837**
Option 3 ID :**630680838838**
Option 4 ID :**630680838836**
Status :**Not Answered**
Chosen Option :**--**

Q.21 Who was the revenue minister during the reign of Akbar?

Ans
✔ 1. Todar Mal
✘ 2. Mulla Do-Piyaza
✘ 3. Abdul Rahim
✘ 4. Tansen

Question ID :**630680412334**
Option 1 ID :**6306801608160**
Option 2 ID :**6306801608162**
Option 3 ID :**6306801608159**
Option 4 ID :**6306801608161**
Status :**Not Answered**
Chosen Option :**--**

Q.22 Which of the following goods needs further transformation in the economic process?

Ans
✘ 1. Capital goods
✔ 2. Intermediate goods
✘ 3. Finished goods
✘ 4. Consumer durable goods

Question ID :**630680324421**
Option 1 ID :**6306801262168**
Option 2 ID :**6306801262166**
Option 3 ID :**6306801262165**
Option 4 ID :**6306801262167**
Status :**Not Answered**
Chosen Option :**--**

Q.23 As per the definition of Census of India, a 'marginal worker' is a person who works for:

Ans
✔ 1. less than 183 days (or six months) in a year
✘ 2. 83 days in a year
✘ 3. eight months in a year
✘ 4. more than 183 days (or six months) in a year

Question ID :**630680409643**
Option 1 ID :**6306801597401**
Option 2 ID :**6306801597404**
Option 3 ID :**6306801597403**
Option 4 ID :**6306801597402**
Status :**Not Answered**
Chosen Option :**--**

Q.24 The Muslim Women (Protection of Rights on Marriage) Act, 2019 deals with subsistence allowance in which of the following Sections?

Ans
✘ 1. Section 7
✘ 2. Section 6
✘ 3. Section 4
✔ 4. Section 5

Question ID :**630680200245**
Option 1 ID :**630680776407**
Option 2 ID :**630680776406**
Option 3 ID :**630680776404**
Option 4 ID :**630680776405**
Status :**Not Answered**
Chosen Option :**--**

Q.25 Which of the following personalities is a Padma Shri awardee folk singer from the state of Uttar Pradesh?

Ans
✗ 1. Gurmeet Bawa
✗ 2. Ila Arun
✓ 3. Ajita Srivastava
✗ 4. Teejan Bai

Question ID :**630680216002**
Option 1 ID :**630680837986**
Option 2 ID :**630680837985**
Option 3 ID :**630680837983**
Option 4 ID :**630680837984**
Status :**Not Answered**
Chosen Option :**--**

Section : **Quantitative Aptitude**

Q.1 If 7845K854 is divisible by 11, then what is the value of K?

Ans
✗ 1. 7
✗ 2. 6
✓ 3. 9
✗ 4. 8

Question ID :**630680112895**
Option 1 ID :**630680437204**
Option 2 ID :**630680437205**
Option 3 ID :**630680437202**
Option 4 ID :**630680437203**
Status :**Answered**
Chosen Option :**3**

Q.2

If A is an acute angle, which of the following is equal to $\frac{\sin A}{1+\cos A}$?

Ans
✗ 1. $\frac{1+\cos A}{\sin A}$
✗ 2. $\frac{1-\sin A}{\cos A}$
✗ 3. $\frac{1+\sin A}{\cos A}$
4. $\frac{1-\cos A}{\sin A}$

Question ID :**630680180208**
Option 1 ID :**630680698579**
Option 2 ID :**630680698577**
Option 3 ID :**630680698576**
Option 4 ID :**630680698578**
Status :**Answered**
Chosen Option :**4**

Q.3 If the equations 4x + (k − 2)y + 3 = 0 and (k − 2)x + 9y − 5 = 0 (k > 0) are parallel, then find the value of $k^2 + 6$.

Ans
✔ 1. 70
✘ 2. 72
✘ 3. 64
✘ 4. 68

Question ID :**630680285536**
Option 1 ID :**6306801110113**
Option 2 ID :**6306801110114**
Option 3 ID :**6306801110111**
Option 4 ID :**6306801110112**
Status :**Answered**
Chosen Option :**1**

Q.4 If x, y and z are positive numbers and $x + y + z = 1$, then the least value of $\frac{1}{x} + \frac{1}{y} + \frac{1}{z}$ is:

Ans
✘ 1. 7
✘ 2. 11
✔ 3. 9
✘ 4. 5

Question ID :**630680413530**
Option 1 ID :**6306801612944**
Option 2 ID :**6306801612947**
Option 3 ID :**6306801612945**
Option 4 ID :**6306801612946**
Status :**Answered**
Chosen Option :**3**

Q.5 If $\frac{7\sin\theta + 4\cos\theta}{9\sin\theta - 2\cos\theta} = \frac{5}{4}$, then the value of $\frac{\tan^2\theta + 5}{\tan^2\theta - 5}$ is:

Ans
✘ 1. $-\frac{769}{2121}$
✘ 2. $\frac{2121}{769}$
✘ 3. $\frac{769}{2121}$
✔ 4. $-\frac{2121}{769}$

Question ID :**630680404034**
Option 1 ID :**6306801575625**
Option 2 ID :**6306801575622**
Option 3 ID :**6306801575624**
Option 4 ID :**6306801575623**
Status :**Answered**
Chosen Option :**4**

Q.6 In aΔPQR, the bisectors of $\angle$Q and $\angle$R meet at point O, inside the triangle. If $\angle$QOR = 107°, then the measure of $\angle$P is:

Ans
✗ 1. 17°
✗ 2. 23°
✓ 3. 34°
✗ 4. 40°

Question ID :**630680404032**
Option 1 ID :**6306801575614**
Option 2 ID :**6306801575615**
Option 3 ID :**6306801575616**
Option 4 ID :**6306801575617**
Status :**Answered**
Chosen Option :**3**

Q.7 Study the given table and answer the question that follows.
The given table shows the production of T-shirts by four companies i.e., C1, C2, C3 and C4 over the four years.

Year	Production (in thousands)			
	C1	C2	C3	C4
2019	243	244	244	240
2020	248	239	236	230
2021	232	240	235	248
2022	242	244	230	242

Which company had the maximum average production of T-shirts during these four years?

Ans
✓ 1. C2
✗ 2. C4
✗ 3. C3
✗ 4. C1

Question ID :**630680428199**
Option 1 ID :**6306801670841**
Option 2 ID :**6306801670843**
Option 3 ID :**6306801670842**
Option 4 ID :**6306801670840**
Status :**Answered**
Chosen Option :**1**

Q.8 In a clearance sale, a sari whose marked price was ₹10,490 is now sold for ₹9,441. What is the discount percentage on the sari?

Ans
✓ 1. 10%
✗ 2. 15%
✗ 3. 18%
✗ 4. 12%

Question ID :**630680239486**
Option 1 ID :**630680928898**
Option 2 ID :**630680928896**
Option 3 ID :**630680928897**
Option 4 ID :**630680928895**
Status :**Answered**
Chosen Option :**1**

Q.9 The mean proportional of $8a^2$ and $\frac{18}{a^4}$, where a is a positive number, is _____.

Ans

1. $12a^2$
2. ✔ $\frac{12}{a}$
3. $12a$
4. $\frac{12}{a^2}$

Question ID :**630680428708**
Option 1 ID :**6306801672876**
Option 2 ID :**6306801672879**
Option 3 ID :**6306801672877**
Option 4 ID :**6306801672878**
Status :**Answered**
Chosen Option :**2**

Q.10 A pipe can fill an overhead tank in 12 hours. But due to a leak at the bottom, it is filled in 18 hours. If the tank is full, how much time will the leak take to empty it?

Ans

1. ✔ 36 hours
2. ✘ 63 hours
3. ✘ 7.2 hours
4. ✘ 3.6 hours

Question ID :**6306801047986**
Option 1 ID :**6306804113986**
Option 2 ID :**6306804113989**
Option 3 ID :**6306804113988**
Option 4 ID :**6306804113987**
Status :**Answered**
Chosen Option :**1**

Q.11 A number is first increased by 12% and then increased by 23%. The number, so obtained, is now decreased by 34%. What is the net increase or decrease percent in the original number (nearest to an integer)?

Ans

1. ✘ 10% decrease
2. ✘ 9% increase
3. ✔ 9% decrease
4. ✘ 10% increase

Question ID :**630680427985**
Option 1 ID :**6306801669986**
Option 2 ID :**6306801669984**
Option 3 ID :**6306801669987**
Option 4 ID :**6306801669985**
Status :**Answered**
Chosen Option :**3**

Q.12 Let a + b = 2c, then which of the following expressions is true?

Ans

✔ 1. $a^2 + 2bc = b^2 + 2ac$

✘ 2. $a^2 + 2ac = b^2 + 2bc$

✘ 3. $a^2 - 2bc = b^2 - 2ac$

✘ 4. $a^2 - ac = b^2 - bc$

Question ID :**630680413482**
Option 1 ID :**6306801612752**
Option 2 ID :**6306801612754**
Option 3 ID :**6306801612753**
Option 4 ID :**6306801612755**
Status :**Answered**
Chosen Option :**1**

Q.13 What is the perimeter (in cm, rounded off to one decimal place) of the sector of a circle with a radius of 10 cm and of angle 30°?
(Use π = 3.14)

Ans

✘ 1. 82.8

✘ 2. 35.7

✔ 3. 25.2

✘ 4. 20.4

Question ID :**630680401411**
Option 1 ID :**6306801565433**
Option 2 ID :**6306801565432**
Option 3 ID :**6306801565430**
Option 4 ID :**6306801565431**
Status :**Answered**
Chosen Option :**3**

Q.14

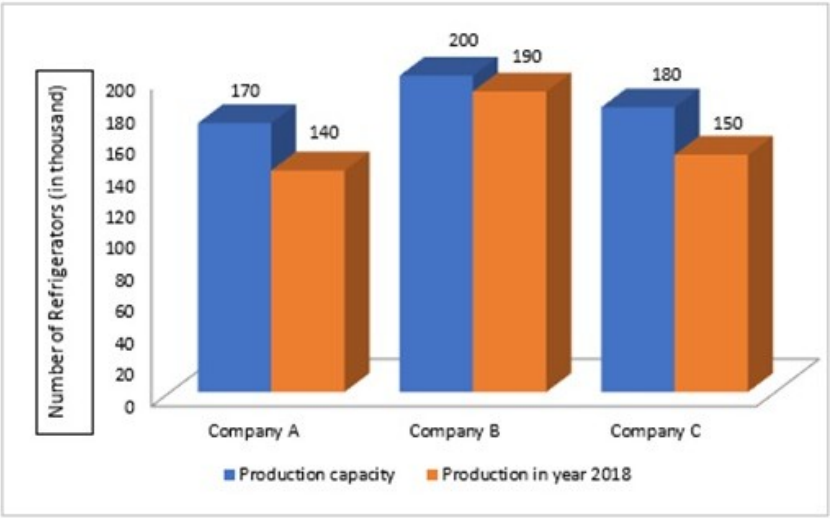

Study the given graph and answer the question that follows.
The graph shows the production of refrigerators by three companies in 2018.

The refrigerators produced by company C form what percentage of the total production?

Ans
✗ 1. 30.25%
✗ 2. 32.56%
✓ 3. 31.25%
✗ 4. 34.35%

Question ID :**630680428210**
Option 1 ID :**6306801670884**
Option 2 ID :**6306801670886**
Option 3 ID :**6306801670885**
Option 4 ID :**6306801670887**
Status :**Answered**
Chosen Option :**3**

Q.15
Simplify:

$$13 - [7 - (4 + 7) - \{7 - (7 - 4 + 7)\} + 14]$$

Ans
✗ 1. 13
✗ 2. 26
✓ 3. 0
✗ 4. 9

Question ID :**630680427990**
Option 1 ID :**6306801670005**
Option 2 ID :**6306801670004**
Option 3 ID :**6306801670007**
Option 4 ID :**6306801670006**
Status :**Answered**
Chosen Option :**3**

Q.16 A stock portfolio consists of four stocks. Stock A represents 20% of the portfolio and has a return of 6%. Stock B represents 30% of the portfolio and has a return of 8%. Stock C represents 20% of the portfolio and has a return of 4%. Stock D represents the remaining 30% of the portfolio and has a negative-return of 5%. What is the average return of the portfolio?

Ans
✗ 1. 3.2%
✗ 2. 2.6%
✗ 3. 3.4%
✓ 4. 2.9%

Question ID :**6306801047989**
Option 1 ID :**6306804114000**
Option 2 ID :**6306804113998**
Option 3 ID :**6306804114001**
Option 4 ID :**6306804113999**
Status :**Not Answered**
Chosen Option :**--**

Q.17

The following table shows the sale (in thousands) of different types of helmets by a shop over the given years.

Type of Helmet/Year	1998	1999	2000	2001	2002
A	78	45	56	63	88
B	58	64	78	60	68
C	46	54	58	64	68
D	76	65	72	78	82
E	87	66	74	80	84

What was the percentage increase in the sale of Helmets C in 2002 as compared to that in 1999?

Ans
1. 26.39%
2. 28.26%
3. 27.62%
✓ 4. 25.93%

Question ID :**630680428152**
Option 1 ID :**6306801670652**
Option 2 ID :**6306801670655**
Option 3 ID :**6306801670654**
Option 4 ID :**6306801670653**
Status :**Answered**
Chosen Option :**4**

Q.18 Two triangles EFG and HIJ are congruent. If the area of ΔEFG is 124 cm^2, then the area of ΔHIJ will be:

Ans
✓ 1. 124 cm^2
✗ 2. 31 cm^2
✗ 3. 248 cm^2
✗ 4. 62 cm^2

Question ID :**630680382705**
Option 1 ID :**6306801491735**
Option 2 ID :**6306801491738**
Option 3 ID :**6306801491737**
Option 4 ID :**6306801491736**
Status :**Answered**
Chosen Option :**1**

Q.19 If $\frac{\sec\alpha + \tan\alpha}{\sec\alpha - \tan\alpha} = \frac{7}{4}$, then find the value of cosec α.

Ans

1. $\frac{1}{3}$
2. $\frac{1}{11}$
3. $\frac{3}{11}$
4. $\frac{11}{3}$

Question ID :**630680526491**
Option 1 ID :**6306802058030**
Option 2 ID :**6306802058031**
Option 3 ID :**6306802058033**
Option 4 ID :**6306802058032**
Status :**Answered**
Chosen Option :**4**

Q.20 If the length, breadth, and height of a cuboid is 8 cm, 4 cm, and 6 cm, respectively, then the volume (in cm^3) of the cuboid is:

Ans

✗ 1. 218

✗ 2. 172

✗ 3. 96

✓ 4. 192

Question ID :**630680421510**
Option 1 ID :**6306801644505**
Option 2 ID :**6306801644506**
Option 3 ID :**6306801644504**
Option 4 ID :**6306801644503**
Status :**Answered**
Chosen Option :**4**

Q.21 Ramesh has ₹18,000. He deposited ₹7,000 in a bank at the rate of 5% per annum and ₹6,000 in other bank at the rate of 6% per annum simple interest. If he received ₹1,160 as simple interest at the end of one year, then the rate of interest per annum on rest of the capital is equal to:

Ans

✗ 1. 8%

✗ 2. 11%

✓ 3. 9%

✗ 4. 10%

Question ID :**630680357947**
Option 1 ID :**6306801393777**
Option 2 ID :**6306801393780**
Option 3 ID :**6306801393778**
Option 4 ID :**6306801393779**
Status :**Answered**
Chosen Option :**3**

Q.22 Find the area (in cm^2) of the sector whose perimeter is $\frac{64}{3}$ cm and central angle is 60°. (Use $\pi = \frac{22}{7}$.)

Ans

1. $\frac{85}{3}$
2. $\frac{47}{3}$
3. $\frac{68}{3}$
4. ✔ $\frac{77}{3}$

Question ID :**630680200522**
Option 1 ID :**630680777446**
Option 2 ID :**630680777443**
Option 3 ID :**630680777444**
Option 4 ID :**630680777445**
Status :**Answered**
Chosen Option :**4**

Q.23 A dishonest shopkeeper claims to sell salt at a rate of ₹25/kg. The cost price of the salt is ₹25/kg. Not satisfied with this, he tries to make profit by removing 200 gm from each kg. What is the shopkeeper's gain percentage?

Ans

1. 30%
2. 20%
3. 15%
4. 25%

Question ID :**630680428984**
Option 1 ID :**6306801673983**
Option 2 ID :**6306801673981**
Option 3 ID :**6306801673980**
Option 4 ID :**6306801673982**
Status :**Answered**
Chosen Option :**4**

Q.24 The given table shows the number of pages printed by four printers in three days.

Days	Printers			
	L	M	N	O
Friday	10,230	9580	7560	9600
Saturday	8540	11,230	6580	7890
Sunday	9235	8264	7546	10,325

If the total number of pages printed by all the given printers together on Wednesday was 15% more than the total number of pages printed by all the given printers together on Saturday, what was the total number of pages printed by all the given printers together on Wednesday?

Ans
1. 40,263
✔ 2. 39,376
3. 38,450
4. 42,577

Question ID :**630680523764**
Option 1 ID :**6306802047209**
Option 2 ID :**6306802047208**
Option 3 ID :**6306802047207**
Option 4 ID :**6306802047210**
Status :**Answered**
Chosen Option :**2**

Q.25 A thief noticed a policeman at a distance of 600 metres. The thief started running and the policeman chased him. The thief and policeman are running at speeds of 12 km/h and 15 km/h, respectively. Find the time (in minutes) required for the policeman to catch the thief.

Ans
✗ 1. 8
✗ 2. 15
✗ 3. 10
✔ 4. 12

Question ID :**630680428499**
Option 1 ID :**6306801672041**
Option 2 ID :**6306801672043**
Option 3 ID :**6306801672042**
Option 4 ID :**6306801672040**
Status :**Answered**
Chosen Option :**4**

Section : **English Comprehension**

Q.1 Select the word segment that can substitute the bracketed word segment correctly and complete the sentence meaningfully.
(Each participant have) performed well.

Ans
✗ 1. Each participant was
✗ 2. Each participant have been
✗ 3. Each participant were
✓ 4. Each participant has

Question ID :**630680186715**
Option 1 ID :**630680723811**
Option 2 ID :**630680723809**
Option 3 ID :**630680723810**
Option 4 ID :**630680723812**
Status :**Answered**
Chosen Option :**4**

Q.2 Select the most appropriate ANTONYM of the given word.
Miserable

Ans
✗ 1. Melodious
✓ 2. Cheerful
✗ 3. Settled
✗ 4. Restrained

Question ID :**630680383233**
Option 1 ID :**6306801493840**
Option 2 ID :**6306801493841**
Option 3 ID :**6306801493842**
Option 4 ID :**6306801493839**
Status :**Answered**
Chosen Option :**2**

Q.3 Select the most appropriate synonym of the bracketed word in the following sentence to fill in the blank.

The elaborate syllabi had to be_____(summarised) to make a presentation in the UGC assessment meeting.

Ans
✗ 1. lengthened
✗ 2. prolonged
✗ 3. expanded
✓ 4. recapitulated

Question ID :**630680310100**
Option 1 ID :**6306801206543**
Option 2 ID :**6306801206541**
Option 3 ID :**6306801206544**
Option 4 ID :**6306801206542**
Status :**Answered**
Chosen Option :**4**

Q.4 Select the most appropriate meaning of the underlined idiom.
Fatima was at her wits' end trying to decide on a serene place for spending the holidays in.

Ans
✔ 1. So worried, confused or annoyed that she does not know what to do next

✘ 2. So calm and composed that she knows what to do next

✘ 3. So worried, confused or annoyed that she insulted others for no reason

✘ 4. So worried, confused or annoyed that she became unconscious

Question ID :**630680374332**
Option 1 ID :**6306801458519**
Option 2 ID :**6306801458520**
Option 3 ID :**6306801458522**
Option 4 ID :**6306801458521**
Status :**Answered**
Chosen Option :**1**

Q.5 Select the most appropriate meaning of the given word.
Edible

Ans
✔ 1. nutritive

✘ 2. mortal

✘ 3. noisome

✘ 4. noxious

Question ID :**630680129837**
Option 1 ID :**630680502941**
Option 2 ID :**630680502939**
Option 3 ID :**630680502938**
Option 4 ID :**630680502940**
Status :**Answered**
Chosen Option :**1**

Q.6 Select the most appropriate synonym of the given word.
Confiscate

Ans
✔ 1. Seize

✘ 2. Destroy

✘ 3. Restock

✘ 4. Titivate

Question ID :**630680214313**
Option 1 ID :**630680831300**
Option 2 ID :**630680831301**
Option 3 ID :**630680831299**
Option 4 ID :**630680831302**
Status :**Answered**
Chosen Option :**1**

Q.7 Select the most appropriate synonym of the given word.
Taut

Ans
✗ 1. Flaccid
✗ 2. Torn
✓ 3. Tight
✗ 4. Slack

Question ID :**630680158482**
Option 1 ID :**630680613454**
Option 2 ID :**630680613453**
Option 3 ID :**630680613455**
Option 4 ID :**630680613452**
Status :**Answered**
Chosen Option :**4**

Q.8 Parts of the following sentence have been given as options. Select the option that contains an error.
The tea at this café is best than at the Costa Café in our office.

Ans
✓ 1. is best than
✗ 2. in our office
✗ 3. The tea at this café
✗ 4. at the Costa Café

Question ID :**630680514374**
Option 1 ID :**6306802010122**
Option 2 ID :**6306802010124**
Option 3 ID :**6306802010121**
Option 4 ID :**6306802010123**
Status :**Answered**
Chosen Option :**1**

Q.9 Select the INCORRECTLY spelt word.

Ans
✗ 1. Accommodate
✗ 2. Millennium
✓ 3. Mischievious
✗ 4. Privilege

Question ID :**630680380999**
Option 1 ID :**6306801484984**
Option 2 ID :**6306801484983**
Option 3 ID :**6306801484985**
Option 4 ID :**6306801484986**
Status :**Answered**
Chosen Option :**3**

Q.10 Which of the following idioms means 'to steal from a shop'?

Ans
✗ 1. Golden opportunity
✗ 2. Black sheep
✓ 3. Five-finger discount
✗ 4. Green thumb

Question ID :**630680252137**
Option 1 ID :**630680978530**
Option 2 ID :**630680978529**
Option 3 ID :**630680978527**
Option 4 ID :**630680978528**
Status :**Answered**
Chosen Option :**3**

Q.11 Parts of the following sentence have been given as options. Select the option that contains an error.
I are dancing with my husband at my sister's wedding.

Ans
✗ 1. husband at my
✗ 2. with my
✓ 3. I are dancing
✗ 4. sister's wedding

Question ID :**630680319121**
Option 1 ID :**6306801241391**
Option 2 ID :**6306801241390**
Option 3 ID :**6306801241389**
Option 4 ID :**6306801241392**
Status :**Answered**
Chosen Option :**3**

Q.12 Select the option that expresses the given sentence in active voice.
He will be made President by the people.

Ans
✓ 1. The people will make him President.
✗ 2. People will be making him the President.
✗ 3. By the people, he shall be made the President.
✗ 4. He will be made President by the people.

Question ID :**630680415157**
Option 1 ID :**6306801619377**
Option 2 ID :**6306801619378**
Option 3 ID :**6306801619375**
Option 4 ID :**6306801619376**
Status :**Answered**
Chosen Option :**1**

Q.13 Select the option that expresses the given sentence in active voice.
The painting was admired by art enthusiasts from around the world.

Ans
✗ 1. The painting was being admired by art enthusiasts from around the world.
✗ 2. Art enthusiasts from around the world have admired the painting.
✓ 3. Art enthusiasts from around the world admired the painting.
✗ 4. The painting has been admired by art enthusiasts from around the world.

Question ID :**630680415191**
Option 1 ID :**6306801619513**
Option 2 ID :**6306801619511**
Option 3 ID :**6306801619514**
Option 4 ID :**6306801619512**
Status :**Answered**
Chosen Option :**3**

Q.14 Parts of a sentence are given below in jumbled order. Arrange the parts in the correct order to form a meaningful sentence.

P. having the opportunity of observing people's
Q. we respect and appreciate their point of views
R. the advantage of travelling different places and
S. culture, custom and lifestyle, is that

Ans
✔ 1. RPSQ
✘ 2. PSQR
✘ 3. SQPR
✘ 4. RQPS

Question ID :**630680134972**
Option 1 ID :**630680522702**
Option 2 ID :**630680522704**
Option 3 ID :**630680522703**
Option 4 ID :**630680522705**
Status :**Answered**
Chosen Option :**1**

Q.15 Select the most appropriate option to substitute the underlined segment in the given sentence.
There are many factories in the <u>operative</u> area of the city.

Ans
✘ 1. serviceable
✘ 2. industrious
✘ 3. mechanical
✔ 4. industrial

Question ID :**630680176817**
Option 1 ID :**630680685482**
Option 2 ID :**630680685481**
Option 3 ID :**630680685480**
Option 4 ID :**630680685483**
Status :**Answered**
Chosen Option :**4**

Q.16 Identify the INCORRECTLY spelt word in the following sentence and select its correct spelling from the given options.
I receieved a parcel in the mail today.

Ans
✔ 1. received
✘ 2. receaved
✘ 3. recived
✘ 4. recieved

Question ID :**630680409943**
Option 1 ID :**6306801598602**
Option 2 ID :**6306801598604**
Option 3 ID :**6306801598603**
Option 4 ID :**6306801598601**
Status :**Answered**
Chosen Option :**1**

Q.17 Select the option that can be used as a one-word substitute for the underlined group of words.
The question papers are placed in the lockers of the school in a way that they can't be reached.

Ans
✗ 1. are irrepressible
✓ 2. are inaccessible
✗ 3. are affordable
✗ 4. are affable

Question ID :**630680158618**
Option 1 ID :**630680613967**
Option 2 ID :**630680613966**
Option 3 ID :**630680613965**
Option 4 ID :**630680613964**
Status :**Answered**
Chosen Option :**2**

Q.18 Select the option that can be used as a one-word substitute for the given group of words.
An order of law requiring people to remain indoors

Ans
✓ 1. Curfew
✗ 2. Restriction
✗ 3. Check in
✗ 4. Limit

Question ID :**630680414761**
Option 1 ID :**6306801617787**
Option 2 ID :**6306801617790**
Option 3 ID :**6306801617789**
Option 4 ID :**6306801617788**
Status :**Answered**
Chosen Option :**1**

Q.19 Select the option that can be used as a one-word substitute for the given group of words.
Morbid compulsion to consume alcohol continuously

Ans
✗ 1. Satyromania
✗ 2. Kleptomania
✓ 3. Dipsomania
✗ 4. Maniac

Question ID :**630680414628**
Option 1 ID :**6306801617255**
Option 2 ID :**6306801617257**
Option 3 ID :**6306801617258**
Option 4 ID :**6306801617256**
Status :**Answered**
Chosen Option :**3**

Q.20 Select the most appropriate homophone to fill in the blank.
He has the_____to express his thoughts.

Ans
✗ 1. rite
✗ 2. write
✗ 3. ride
✓ 4. right

Question ID :**630680158494**
Option 1 ID :**630680613502**
Option 2 ID :**630680613501**
Option 3 ID :**630680613503**
Option 4 ID :**630680613500**
Status :**Answered**
Chosen Option :**4**

Comprehension:

In the following passage, some words have been deleted. Read the passage carefully and select the most appropriate option to fill in each blank.
Tea prices in the domestic (1)_____continue to rule high in the current year despite the expectation of a higher production as compared to the previous year. During the past three months, tea prices have been (2)_____with the prices of other companies. Unlike last year, tea prices have generally shown (3) _____, when tea prices rose dramatically, this year, prices seem to have (4)_____at a rather high level. In the subsequent four months, the (5)_____average price showed a downtrend.

SubQuestion No : 21

Q.21 Select the most appropriate option to fill in blank number 1.

Ans
✗ 1. field
✗ 2. zone
✗ 3. area
✓ 4. market

Question ID :**630680168584**
Option 1 ID :**630680652947**
Option 2 ID :**630680652945**
Option 3 ID :**630680652944**
Option 4 ID :**630680652946**
Status :**Answered**
Chosen Option :**4**

Comprehension:

In the following passage, some words have been deleted. Read the passage carefully and select the most appropriate option to fill in each blank.
Tea prices in the domestic (1)_____continue to rule high in the current year despite the expectation of a higher production as compared to the previous year. During the past three months, tea prices have been (2)_____with the prices of other companies. Unlike last year, tea prices have generally shown (3) _____, when tea prices rose dramatically, this year, prices seem to have (4)_____at a rather high level. In the subsequent four months, the (5)_____average price showed a downtrend.

SubQuestion No : 22

Q.22 Select the most appropriate option to fill in blank number 2.

Ans
✓ 1. aligning
✗ 2. favouring
✗ 3. encountering
✗ 4. countering

Question ID :**630680168585**
Option 1 ID :**630680652949**
Option 2 ID :**630680652951**
Option 3 ID :**630680652948**
Option 4 ID :**630680652950**
Status :**Answered**
Chosen Option :**1**

Comprehension:

In the following passage, some words have been deleted. Read the passage carefully and select the most appropriate option to fill in each blank.
Tea prices in the domestic (1)_____continue to rule high in the current year despite the expectation of a higher production as compared to the previous year. During the past three months, tea prices have been (2)_____with the prices of other companies. Unlike last year, tea prices have generally shown (3) _____, when tea prices rose dramatically, this year, prices seem to have (4)_____at a rather high level. In the subsequent four months, the (5)_____average price showed a downtrend.

SubQuestion No : 23

Q.23 Select the most appropriate option to fill in blank number 3.

Ans
✗ 1. an innate
✗ 2. a reduction
✗ 3. an inflow
✓ 4. an uptrend

Question ID :**630680168586**
Option 1 ID :**630680652954**
Option 2 ID :**630680652952**
Option 3 ID :**630680652953**
Option 4 ID :**630680652955**
Status :**Answered**
Chosen Option :**4**

Comprehension:

In the following passage, some words have been deleted. Read the passage carefully and select the most appropriate option to fill in each blank.
Tea prices in the domestic (1)_____continue to rule high in the current year despite the expectation of a higher production as compared to the previous year. During the past three months, tea prices have been (2)_____with the prices of other companies. Unlike last year, tea prices have generally shown (3) _____, when tea prices rose dramatically, this year, prices seem to have (4)_____at a rather high level. In the subsequent four months, the (5)_____average price showed a downtrend.

SubQuestion No : 24

Q.24 Select the most appropriate option to fill in blank number 4.

Ans
✓ 1. stabilised
✗ 2. moderated
✗ 3. abated
✗ 4. equated

Question ID :**630680168587**
Option 1 ID :**630680652958**
Option 2 ID :**630680652957**
Option 3 ID :**630680652956**
Option 4 ID :**630680652959**
Status :**Answered**
Chosen Option :**1**

Comprehension:

In the following passage, some words have been deleted. Read the passage carefully and select the most appropriate option to fill in each blank.
Tea prices in the domestic (1)_____continue to rule high in the current year despite the expectation of a higher production as compared to the previous year. During the past three months, tea prices have been (2)_____with the prices of other companies. Unlike last year, tea prices have generally shown (3) _____, when tea prices rose dramatically, this year, prices seem to have (4)_____at a rather high level. In the subsequent four months, the (5)_____average price showed a downtrend.

SubQuestion No : 25

Q.25 Select the most appropriate option to fill in blank number 5.

Ans

✗ 1. yearly

✗ 2. half yearly

✗ 3. weekly

✓ 4. monthly

Question ID :**630680168588**
Option 1 ID :**630680652962**
Option 2 ID :**630680652963**
Option 3 ID :**630680652961**
Option 4 ID :**630680652960**
Status :**Answered**
Chosen Option :**4**