Andini Ramadhanti

19051397029

D4 MI 19 A

TUGAS BINARY TREE

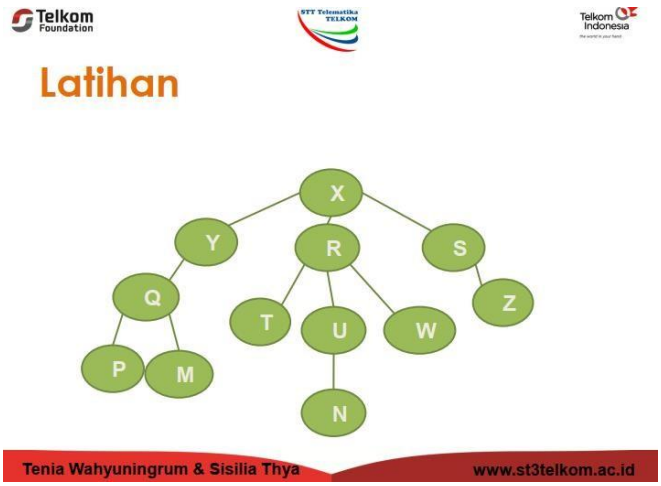

- Ancestor (N) = U, R, X
- Descendant (Y) = Q, P, M
- Parent (Z) = S
- Child (Q) = P, M
- Sibling (U) = T, W
- Size = 12
- Height = 4
- Root = X
- Leaf = P, M, T, N, W, Z
- Degree (R) = 4

Notasi Tingkat

X	Y	Q	P M
	R	T U W	N
	S	Z	

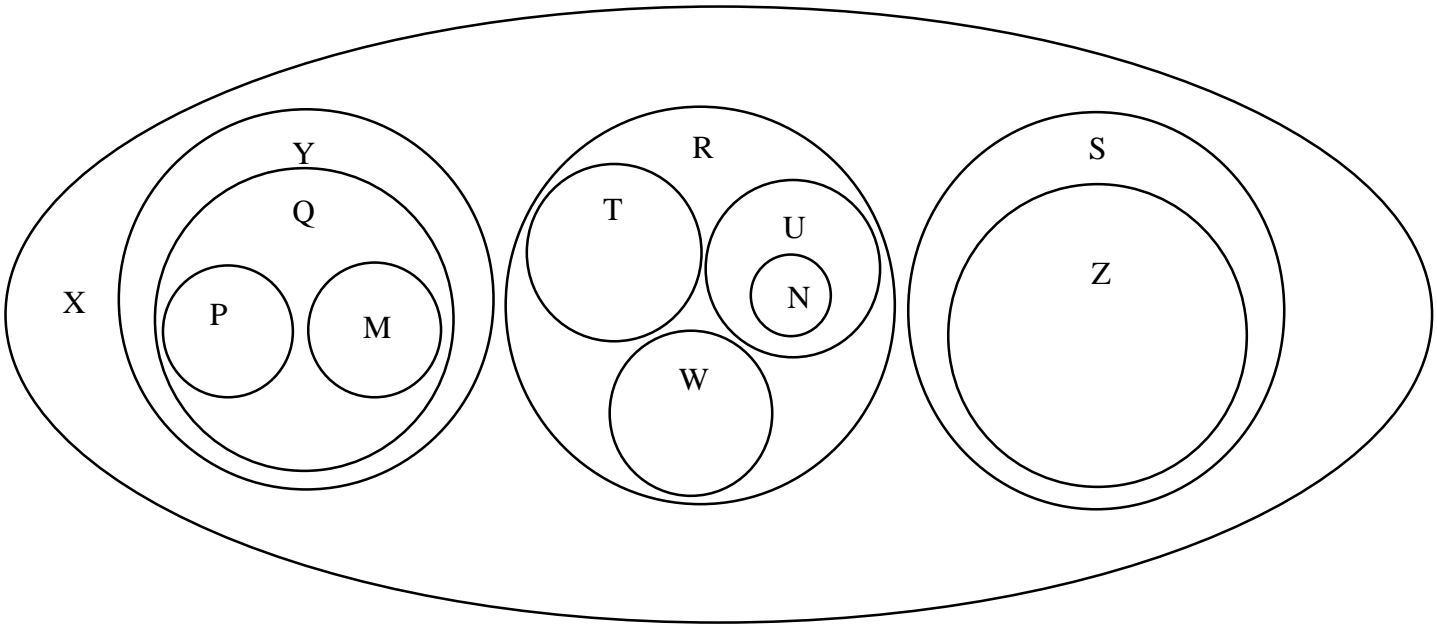

Diagram Venn

Notasi Kurung

(X(Y(Q(P,M)),R(T,U(N),W),S(Z)))

Latihan

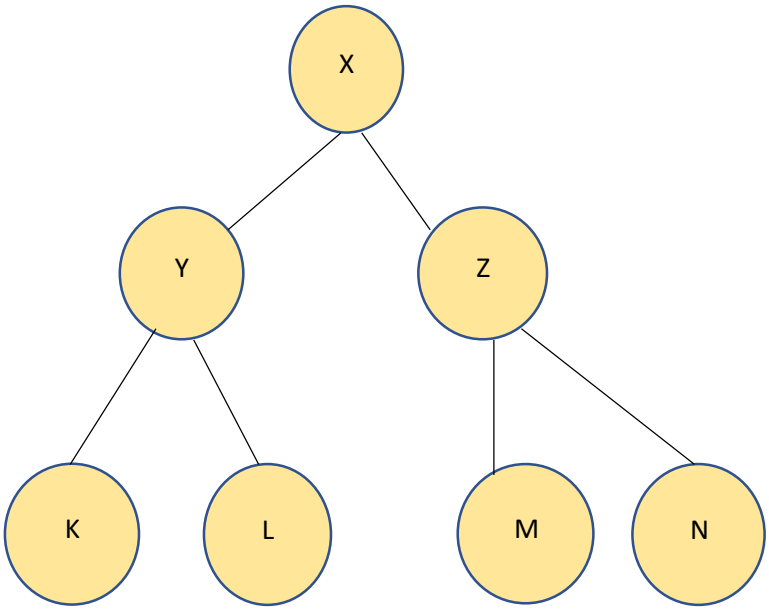

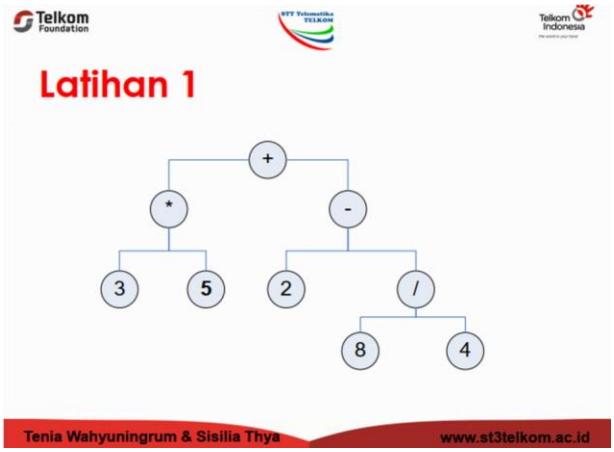

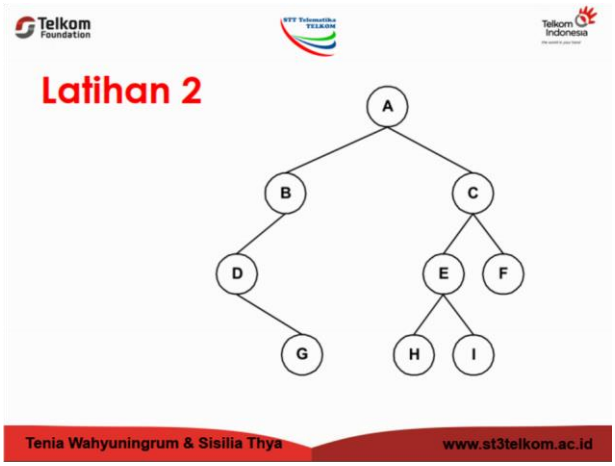

- Gambarkan pohon biner dengan ketentuan sbb :
  - Ancestor (M) = Z, X
  - Descendant (Y) = K, L
  - Parent (N) = Z
  - Child (Z) = M, N
  - Sibling (Y) = Z
  - Size = 7
  - Height = 3
  - Root = X
  - Leaf = K, L, M, N

Latihan 1

- Preorder Traversal = + * 3 5 – 2 / 8 4
- Inorder Traversal = 3 * 5 + 2 – 8 / 4
- Postorder Traversal = 3 5 * 2 8 4 / - +

Latihan 2

- Preorder Traversal = A B D G C E H I F
- Inorder Traversal = G D B A H I E C F
- Postorder Traversal = G D B H I E F C A