**Task:retrieve_value Encoding:color_nominal**

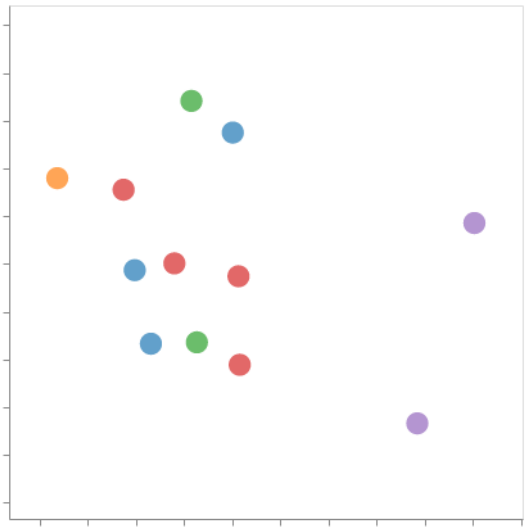

EncQA Question: How many Purple circles are present?

Formatted Text Prompt: Answer using only a single number.
How many Purple circles are present?

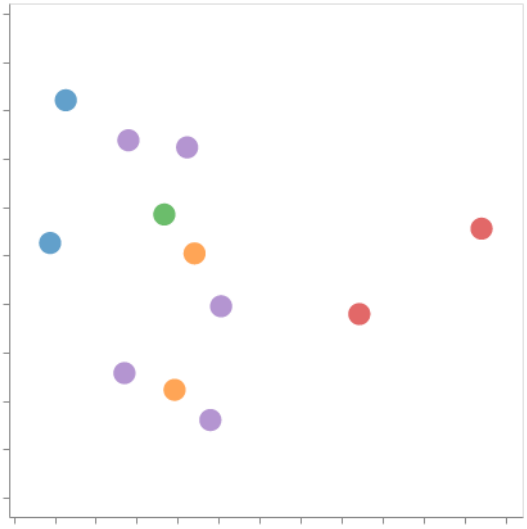

EncQA Question: How many Blue circles are present?

Formatted Text Prompt: Answer using only a single number.
How many Blue circles are present?

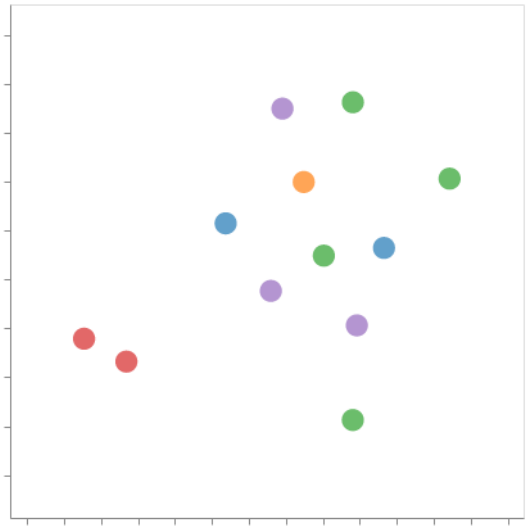

EncQA Question: How many Green circles are present?

Formatted Text Prompt: Answer using only a single number.
How many Green circles are present?

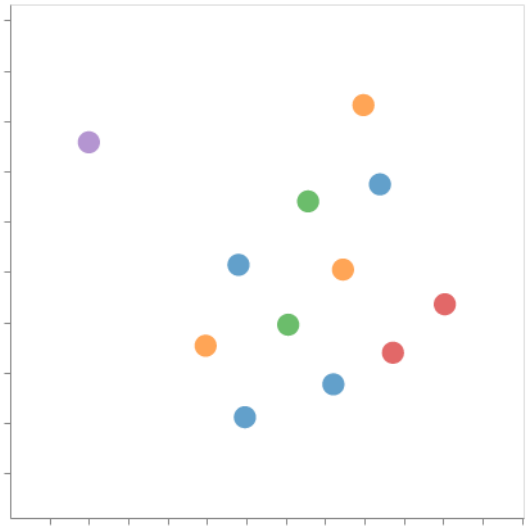

EncQA Question: How many Red circles are present?

Formatted Text Prompt: Answer using only a single number.
How many Red circles are present?

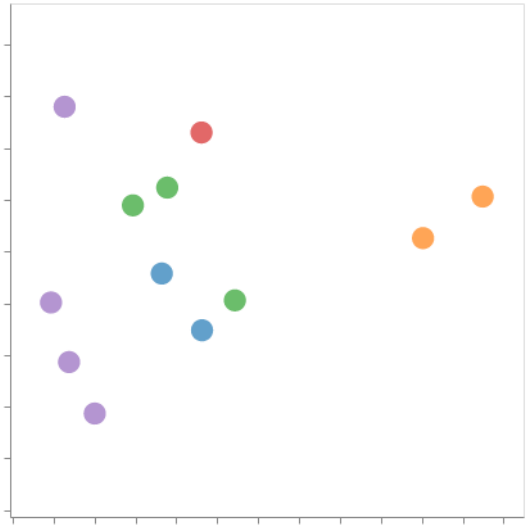

EncQA Question: How many Blue circles are present?

Formatted Text Prompt: Answer using only a single number.
How many Blue circles are present?

## Task:retrieve_value Encoding:color_quantitative

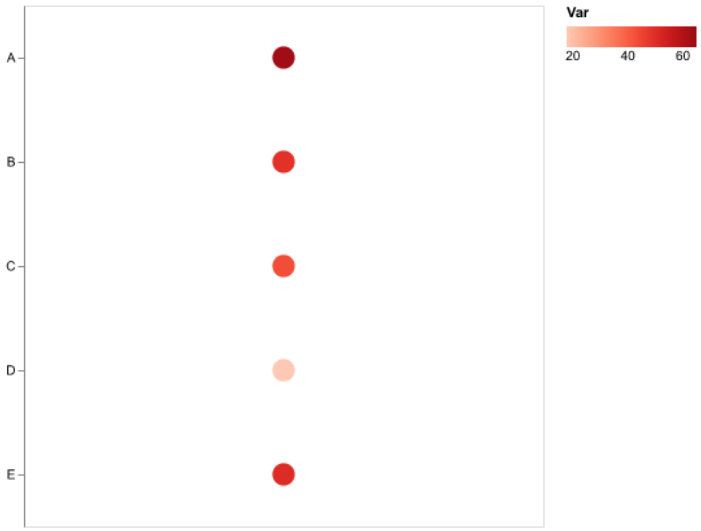


EncQA Question: What is the value of Var at B?

Formatted Text Prompt: Answer using only a single number.
What is the value of Var at B?

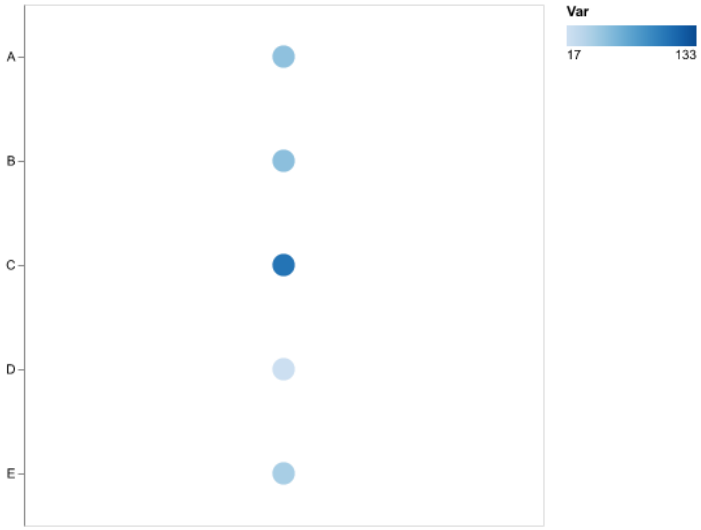


EncQA Question: What is the value of Var at A?

Formatted Text Prompt: Answer using only a single number.
What is the value of Var at A?

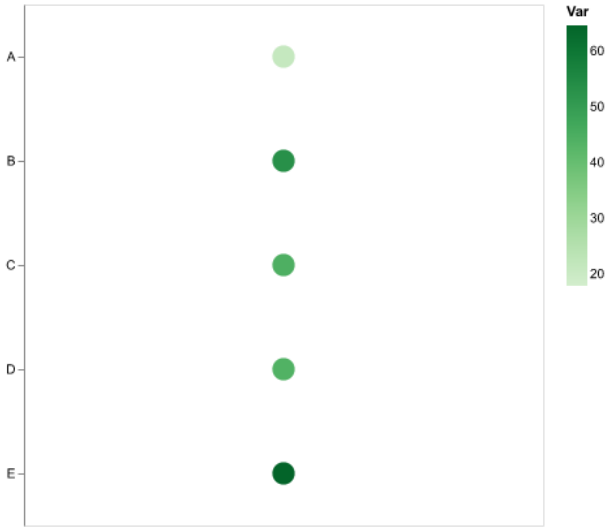


EncQA Question: What is the value of Var at C?

Formatted Text Prompt: Answer using only a single number.
What is the value of Var at C?

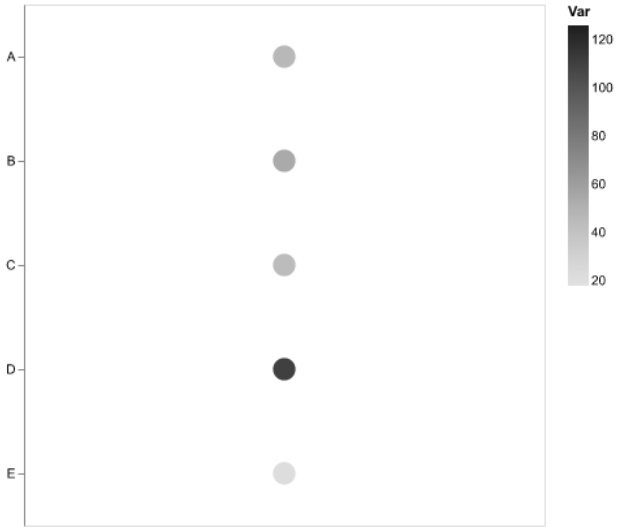


EncQA Question: What is the value of Var at C?

Formatted Text Prompt: Answer using only a single number.
What is the value of Var at C?

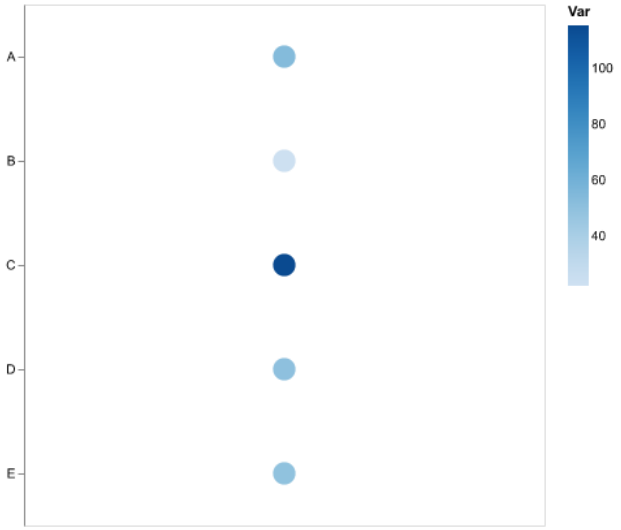


EncQA Question: What is the value of Var at E?

Formatted Text Prompt: Answer using only a single number.
What is the value of Var at E?

## Task:retrieve_value Encoding:position

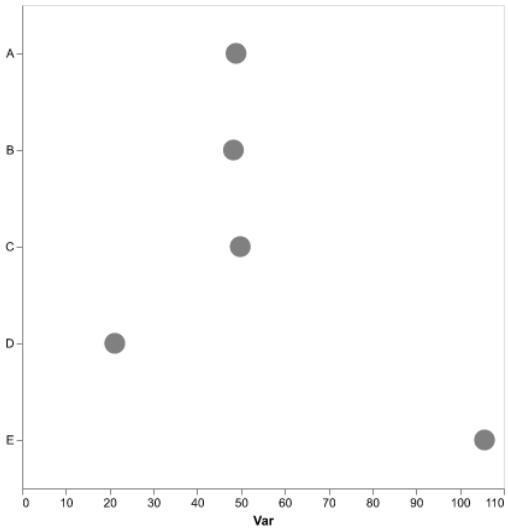

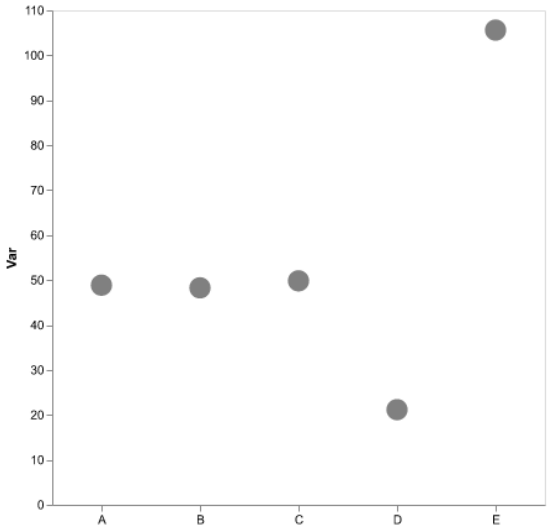

EncQA Question: What is the value of Var at B?

Formatted Text Prompt: Answer using only a single number.
What is the value of Var at B?

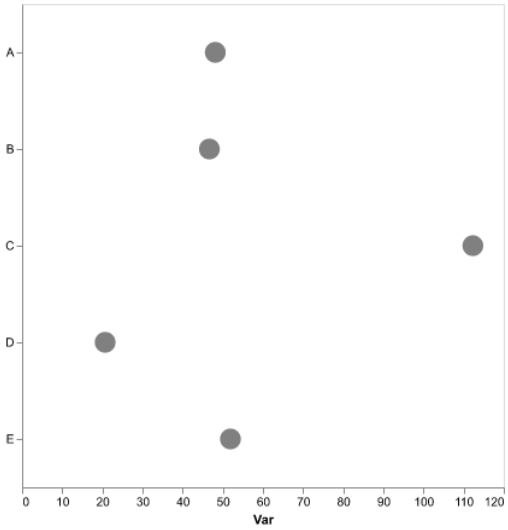

EncQA Question: What is the value of Var at B?

Formatted Text Prompt: Answer using only a single number.
What is the value of Var at B?

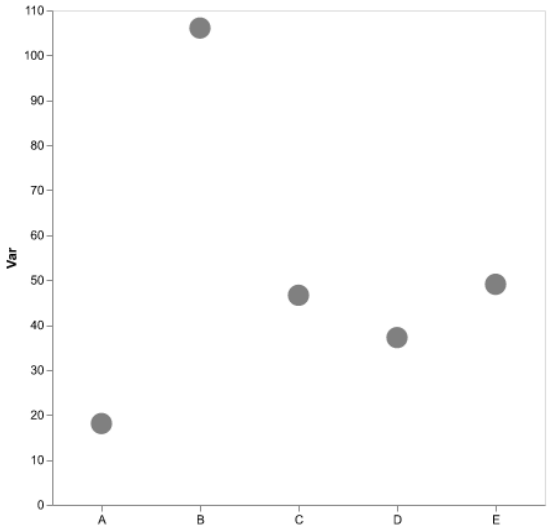

EncQA Question: What is the value of Var at A?

Formatted Text Prompt: Answer using only a single number.
What is the value of Var at A?

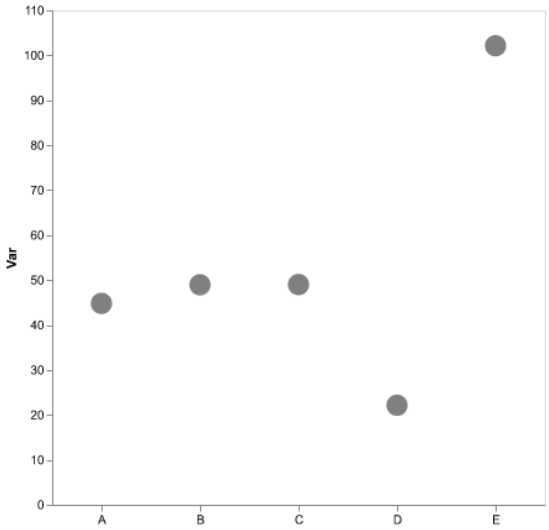

EncQA Question: What is the value of Var at E?

Formatted Text Prompt: Answer using only a single number.
What is the value of Var at E?

EncQA Question: What is the value of Var at B?

Formatted Text Prompt: Answer using only a single number.
What is the value of Var at B?

## Task:retrieve_value Encoding:area

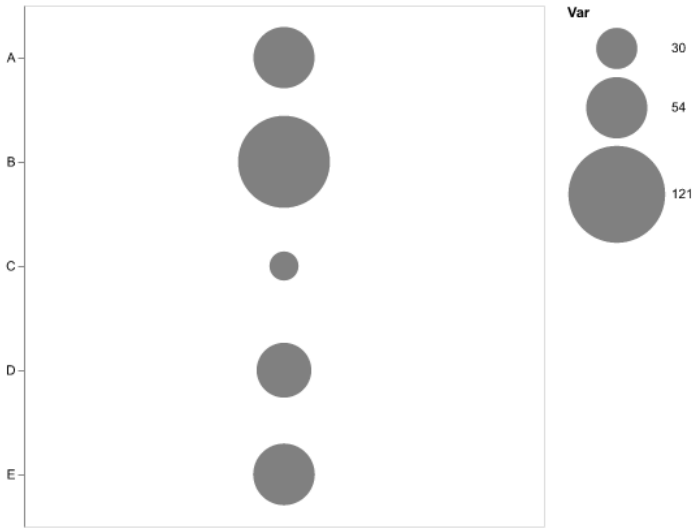

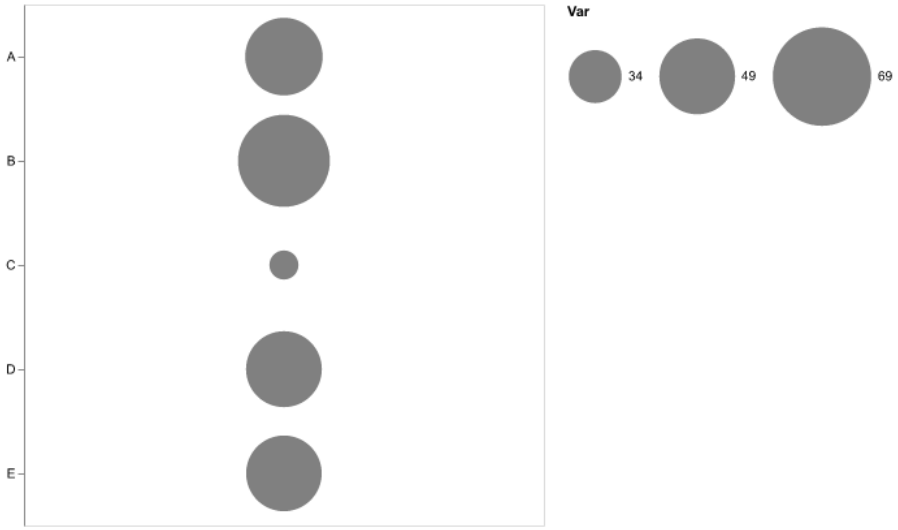

EncQA Question: What is the value of Var at D?

Formatted Text Prompt: Answer using only a single number.
What is the value of Var at D?

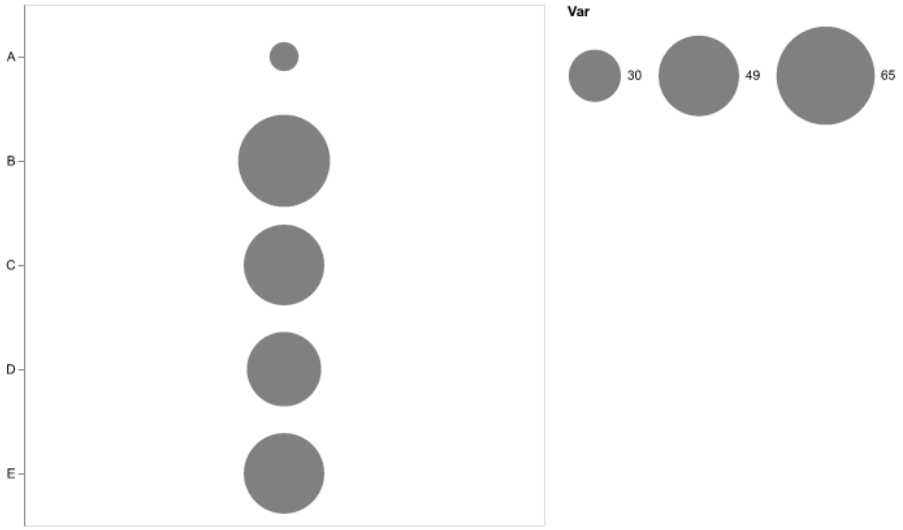

EncQA Question: What is the value of Var at A?

Formatted Text Prompt: Answer using only a single number.
What is the value of Var at A?

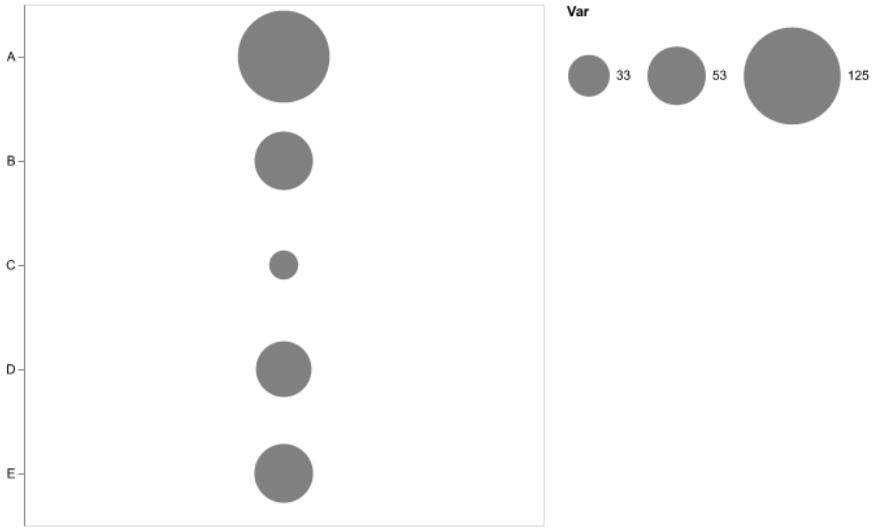

EncQA Question: What is the value of Var at C?

Formatted Text Prompt: Answer using only a single number.
What is the value of Var at C?

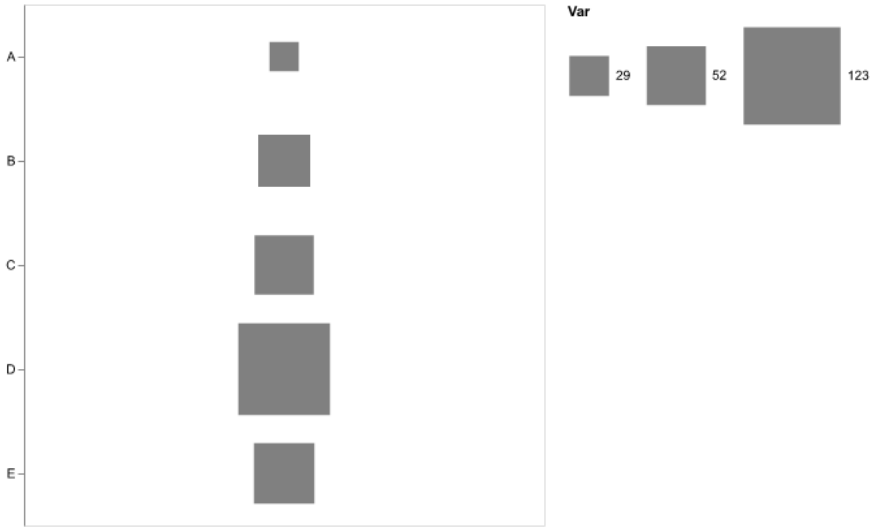

EncQA Question: What is the value of Var at C?

Formatted Text Prompt: Answer using only a single number.
What is the value of Var at C?

EncQA Question: What is the value of Var at E?

Formatted Text Prompt: Answer using only a single number.
What is the value of Var at E?

## Task:retrieve_value Encoding:shape

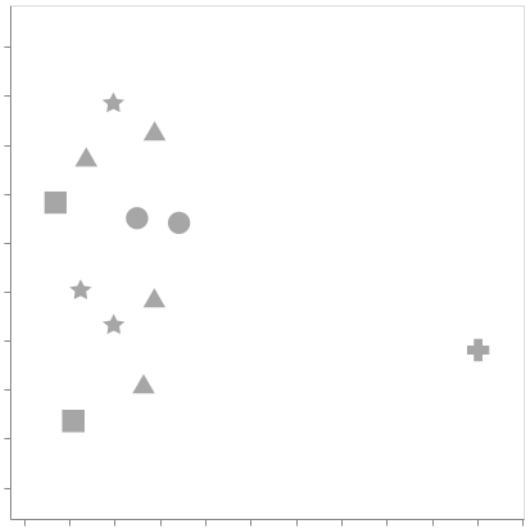

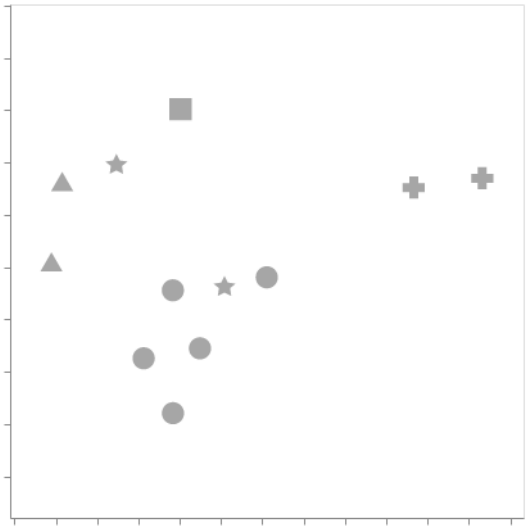

EncQA Question: How many cross shapes are present?

Formatted Text Prompt: Answer using only a single number.
How many cross shapes are present?

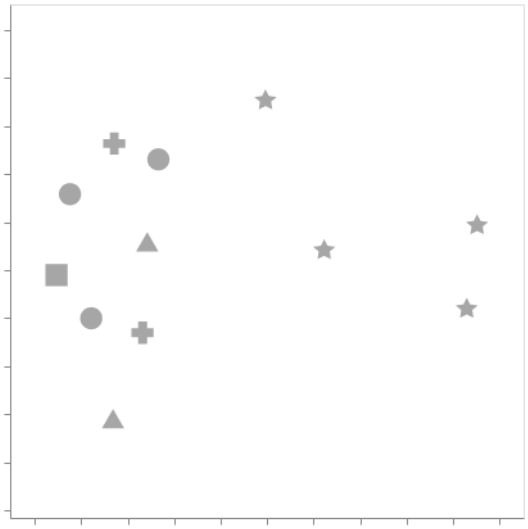

EncQA Question: How many triangle shapes are present?

Formatted Text Prompt: Answer using only a single number.
How many triangle shapes are present?

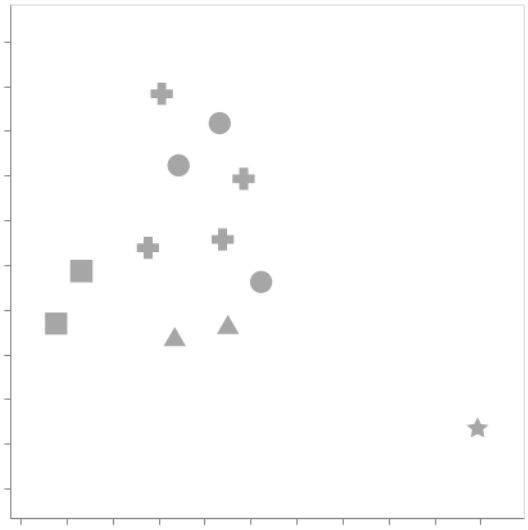

EncQA Question: How many star shapes are present?

Formatted Text Prompt: Answer using only a single number.
How many star shapes are present?

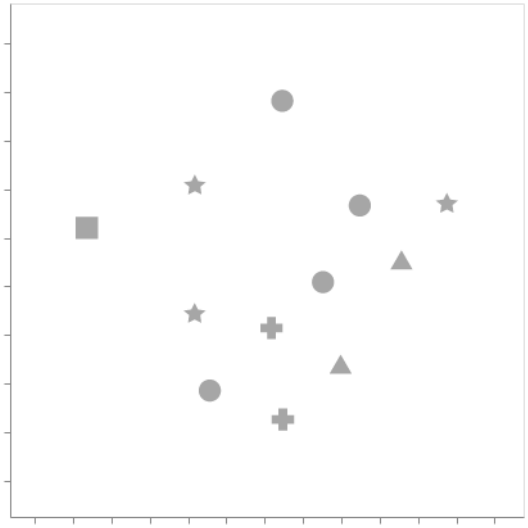

EncQA Question: How many triangle shapes are present?

Formatted Text Prompt: Answer using only a single number.
How many triangle shapes are present?

EncQA Question: How many cross shapes are present?

Formatted Text Prompt: Answer using only a single number.
How many cross shapes are present?

## Task:retrieve_value Encoding:length

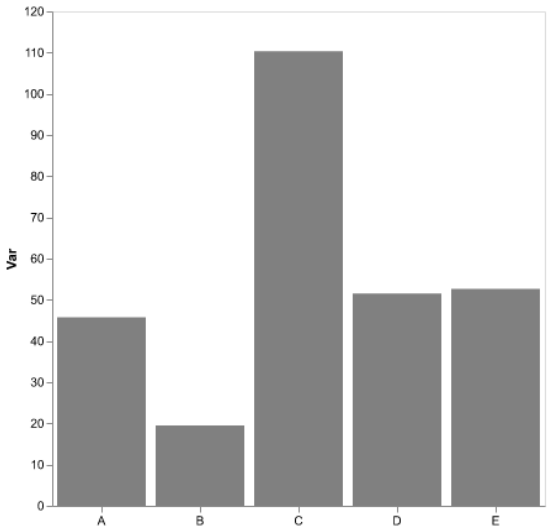

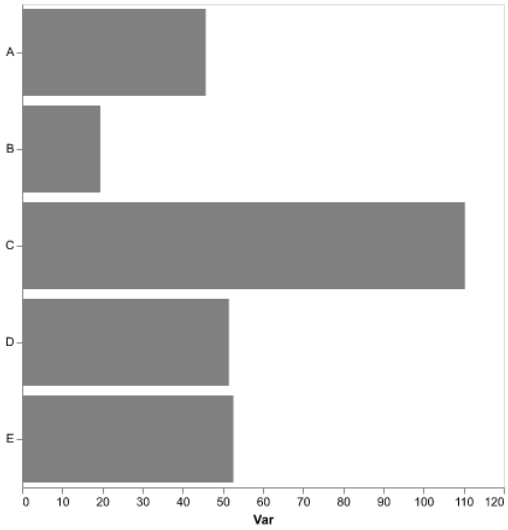

EncQA Question: What is the value of Var at A?

Formatted Text Prompt: Answer using only a single number.
What is the value of Var at A?

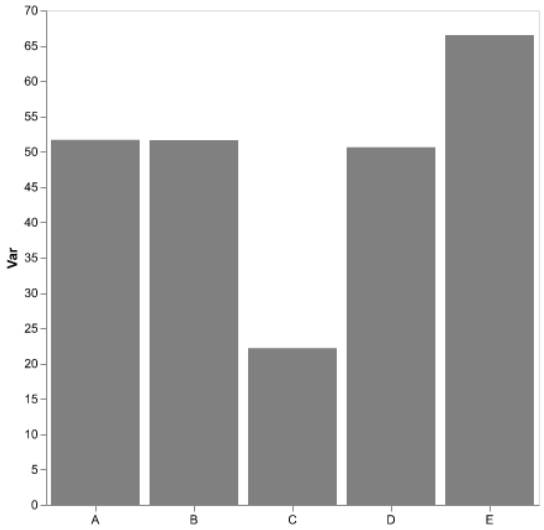

EncQA Question: What is the value of Var at E?

Formatted Text Prompt: Answer using only a single number.
What is the value of Var at E?

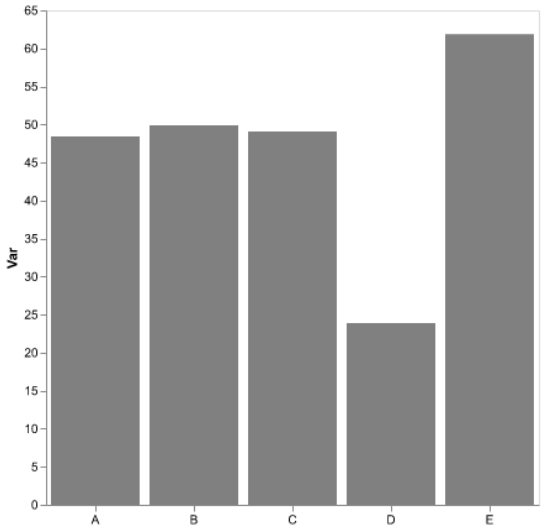

EncQA Question: What is the value of Var at E?

Formatted Text Prompt: Answer using only a single number.
What is the value of Var at E?

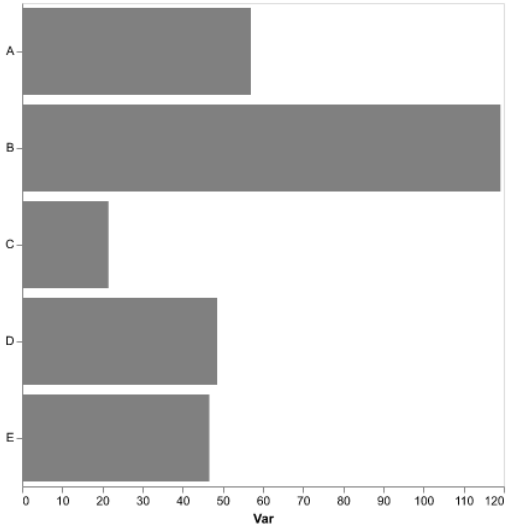

EncQA Question: What is the value of Var at C?

Formatted Text Prompt: Answer using only a single number.
What is the value of Var at C?

EncQA Question: What is the value of Var at A?

Formatted Text Prompt: Answer using only a single number.
What is the value of Var at A?

## Task:find_extrema Encoding:color_nominal

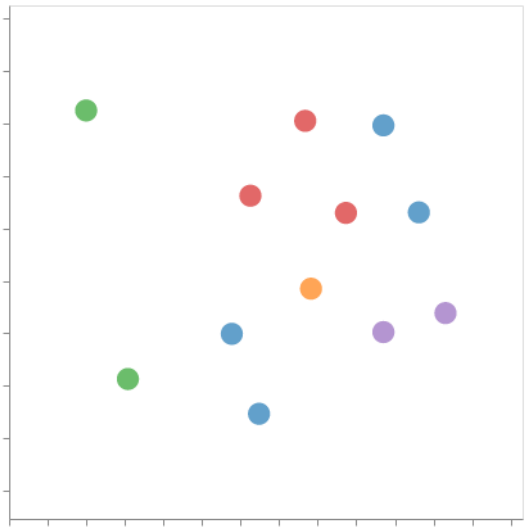

EncQA Question: which color has the least observations?

Formatted Text Prompt: Answer using only a single word or letter from the options provided.
which color has the least observations?
Options: Red, Green, Purple, Orange

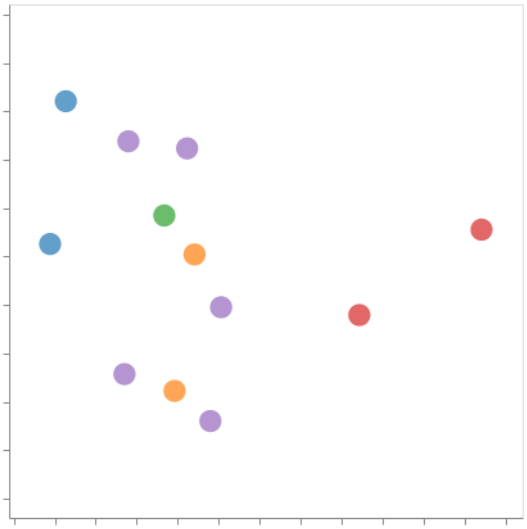

EncQA Question: which color has the most observations?

Formatted Text Prompt: Answer using only a single word or letter from the options provided.
which color has the most observations?
Options: Purple, Green, Red, Blue

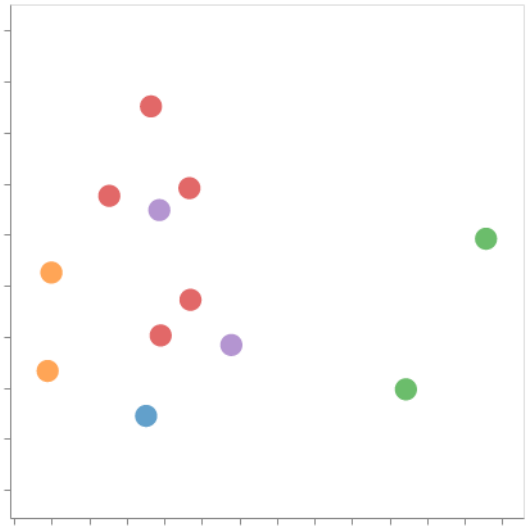

EncQA Question: which color has the most observations?

Formatted Text Prompt: Answer using only a single word or letter from the options provided.
which color has the most observations?
Options: Green, Blue, Orange, Red

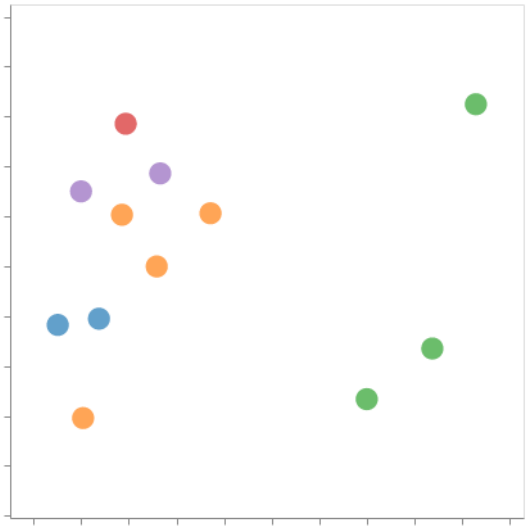

EncQA Question: which color has the most observations?

Formatted Text Prompt: Answer using only a single word or letter from the options provided.
which color has the most observations?
Options: Red, Purple, Orange, Green

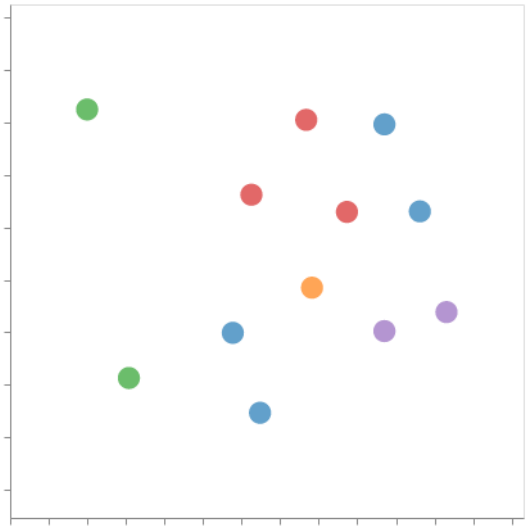

EncQA Question: which color has the most observations?

Formatted Text Prompt: Answer using only a single word or letter from the options provided.
which color has the most observations?
Options: Purple, Red, Blue, Orange

## Task:find_extrema Encoding:color_quantitative

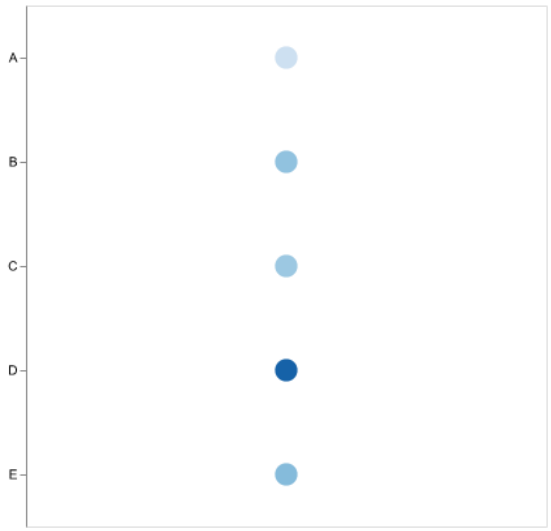


EncQA Question: which circle has the lightest color?

Formatted Text Prompt: Answer using only a single word or letter from the options provided.
which circle has the lightest color?
Options: A, E, C, D

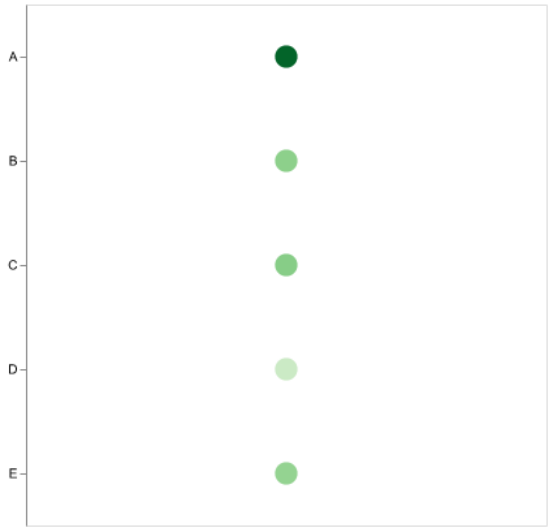


EncQA Question: which circle has the lightest color?

Formatted Text Prompt: Answer using only a single word or letter from the options provided.
which circle has the lightest color?
Options: D, A, E, C

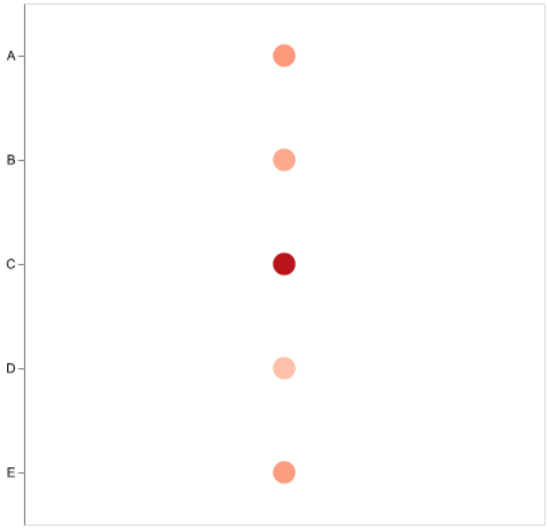


EncQA Question: which circle has the darkest color?

Formatted Text Prompt: Answer using only a single word or letter from the options provided.
which circle has the darkest color?
Options: D, A, C, E

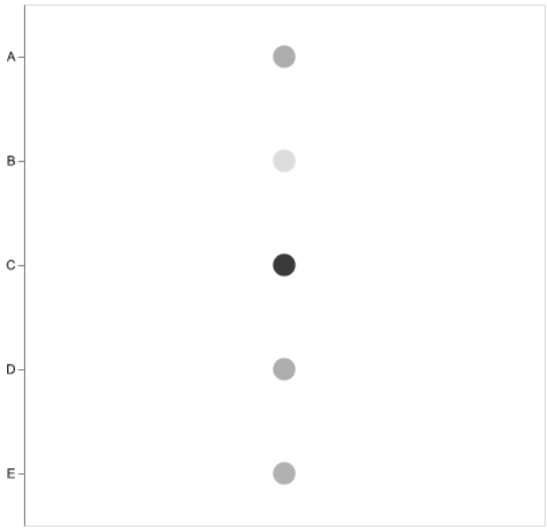


EncQA Question: which circle has the lightest color?

Formatted Text Prompt: Answer using only a single word or letter from the options provided.
which circle has the lightest color?
Options: C, B, E, A

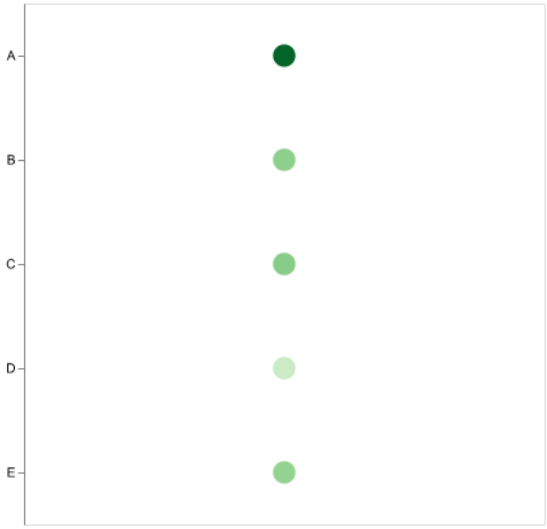


EncQA Question: which circle has the darkest color?

Formatted Text Prompt: Answer using only a single word or letter from the options provided.
which circle has the darkest color?
Options: A, C, B, E

## Task:find_extrema Encoding:position

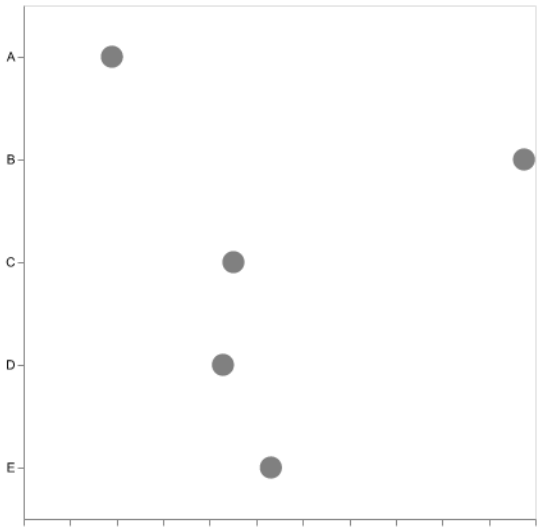


EncQA Question: which circle is closest to the left?

Formatted Text Prompt: Answer using only a single word or letter from the options provided.
which circle is closest to the left?
Options: A, B, C, E

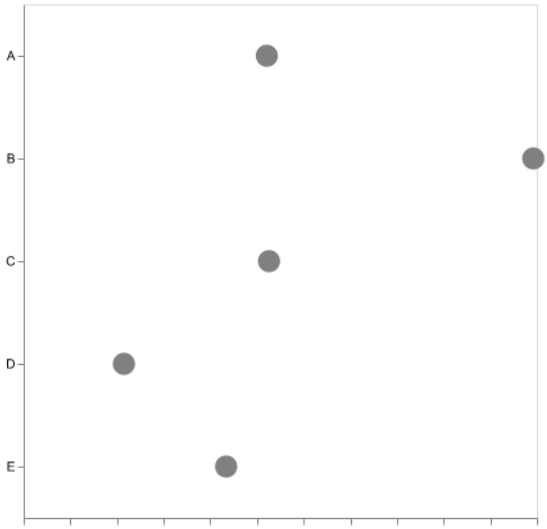


EncQA Question: which circle is closest to the right?

Formatted Text Prompt: Answer using only a single word or letter from the options provided.
which circle is closest to the right?
Options: D, B, C, E

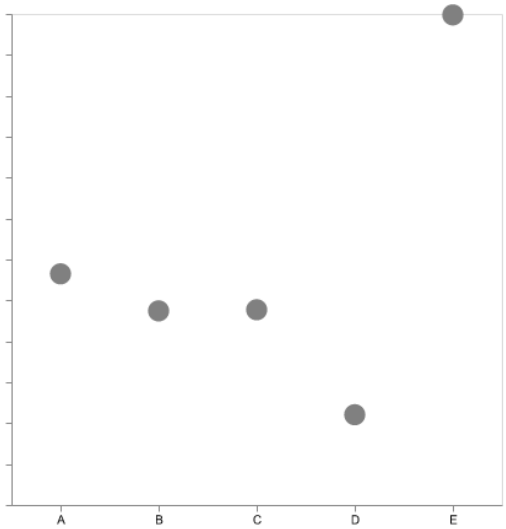


EncQA Question: which circle is closest to the top?

Formatted Text Prompt: Answer using only a single word or letter from the options provided.
which circle is closest to the top?
Options: D, E, A, C

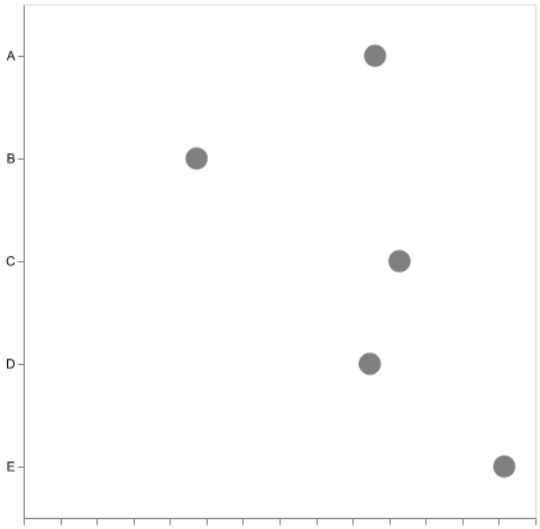


EncQA Question: which circle is closest to the right?

Formatted Text Prompt: Answer using only a single word or letter from the options provided.
which circle is closest to the right?
Options: C, D, B, E

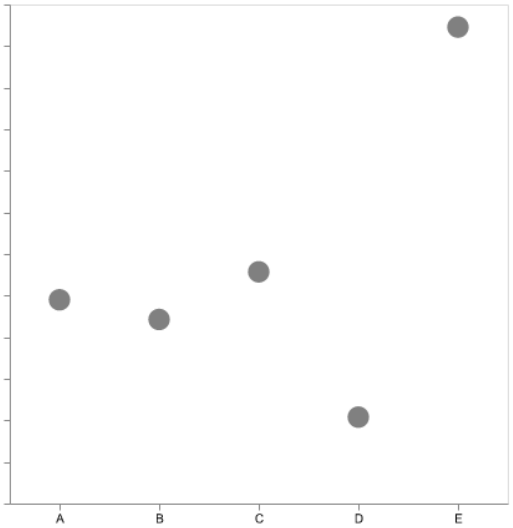


EncQA Question: which circle is closest to the bottom?

Formatted Text Prompt: Answer using only a single word or letter from the options provided.
which circle is closest to the bottom?
Options: A, C, E, D

## Task:find_extrema Encoding:area

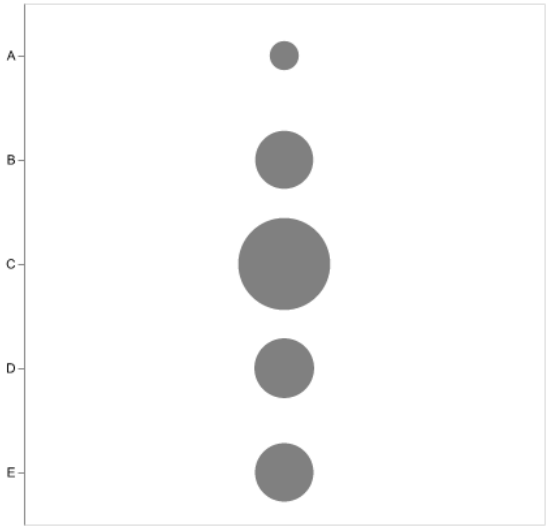


EncQA Question: which circle has the smallest area?

Formatted Text Prompt: Answer using only a single word or letter from the options provided.
which circle has the smallest area?
Options: A, D, E, B

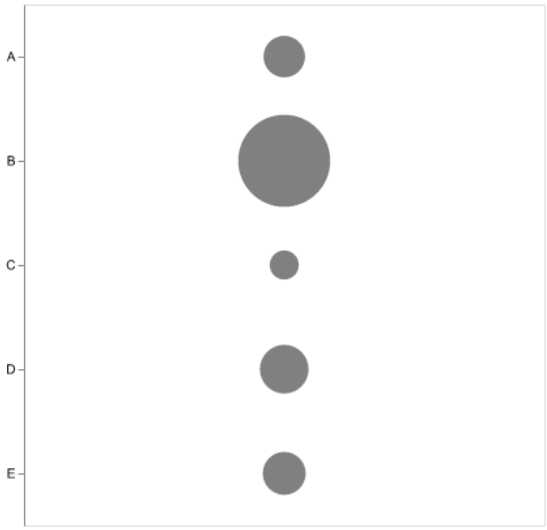


EncQA Question: which circle has the largest area?

Formatted Text Prompt: Answer using only a single word or letter from the options provided.
which circle has the largest area?
Options: A, B, C, D

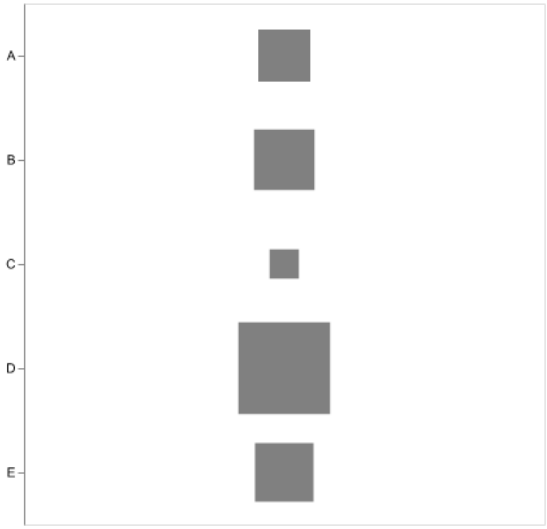


EncQA Question: which square has the smallest area?

Formatted Text Prompt: Answer using only a single word or letter from the options provided.
which square has the smallest area?
Options: D, E, B, C

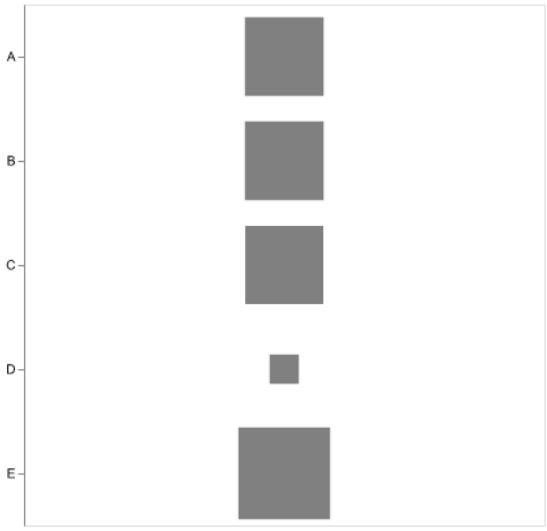


EncQA Question: which square has the largest area?

Formatted Text Prompt: Answer using only a single word or letter from the options provided.
which square has the largest area?
Options: A, E, B, D

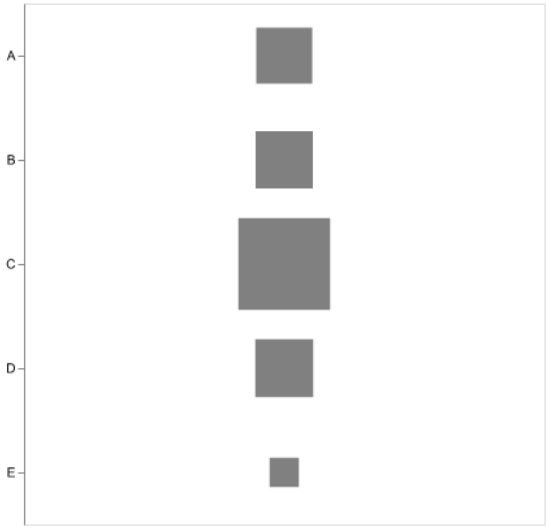


EncQA Question: which square has the largest area?

Formatted Text Prompt: Answer using only a single word or letter from the options provided.
which square has the largest area?
Options: E, C, A, B

## Task:find_extrema Encoding:shape

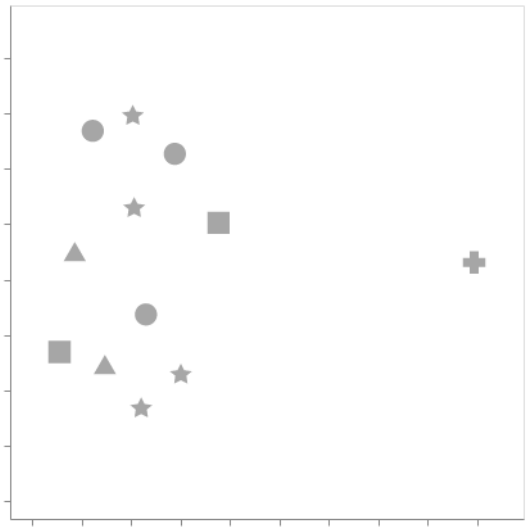

EncQA Question: which shape has the most observations?

Formatted Text Prompt: Answer using only a single word or letter from the options provided.
which shape has the most observations?
Options: circle, cross, triangle, star

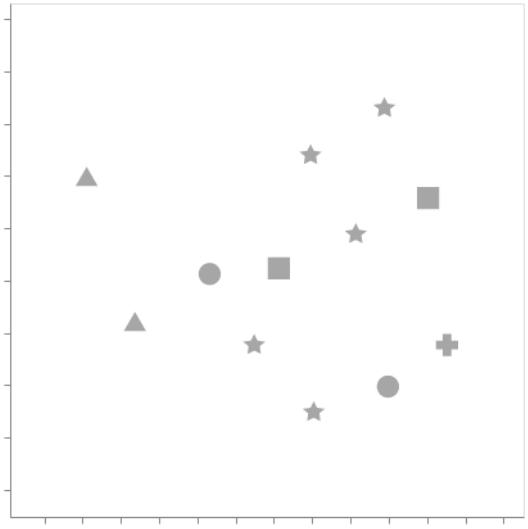

EncQA Question: which shape has the least observations?

Formatted Text Prompt: Answer using only a single word or letter from the options provided.
which shape has the least observations?
Options: triangle, cross, star, circle

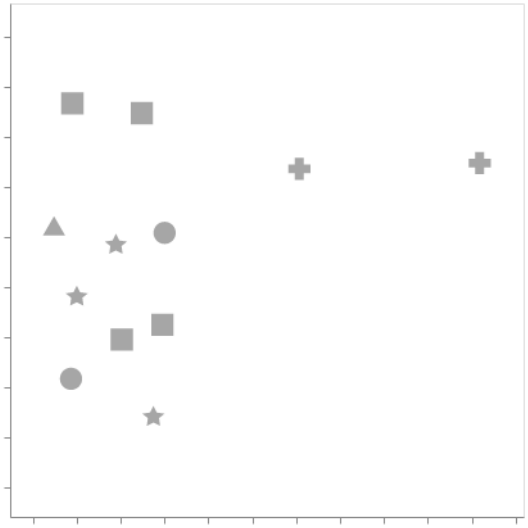

EncQA Question: which shape has the most observations?

Formatted Text Prompt: Answer using only a single word or letter from the options provided.
which shape has the most observations?
Options: triangle, star, square, circle

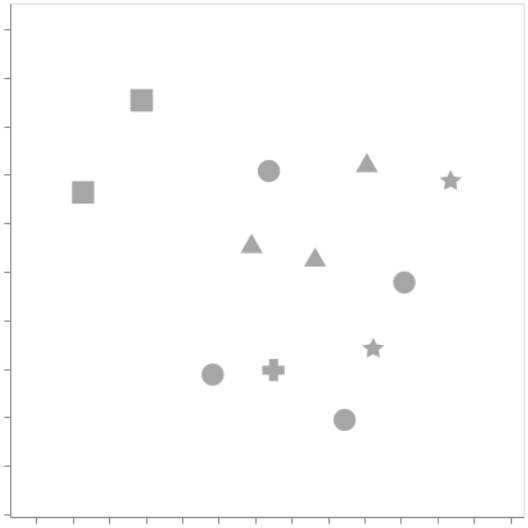

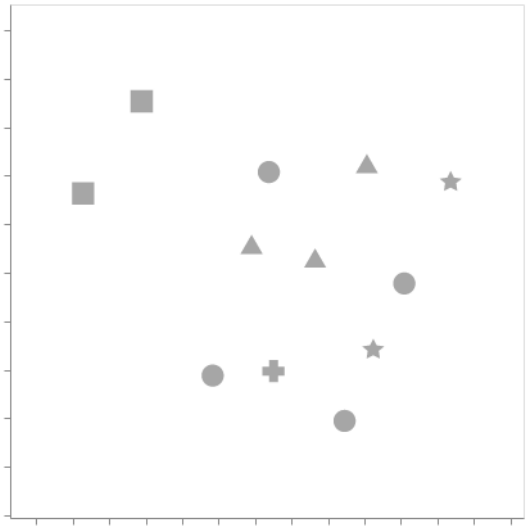

EncQA Question: which shape has the least observations?

Formatted Text Prompt: Answer using only a single word or letter from the options provided.
which shape has the least observations?
Options: star, circle, triangle, cross

EncQA Question: which shape has the most observations?

Formatted Text Prompt: Answer using only a single word or letter from the options provided.
which shape has the most observations?
Options: circle, square, star, cross

## Task:find_extrema Encoding:length

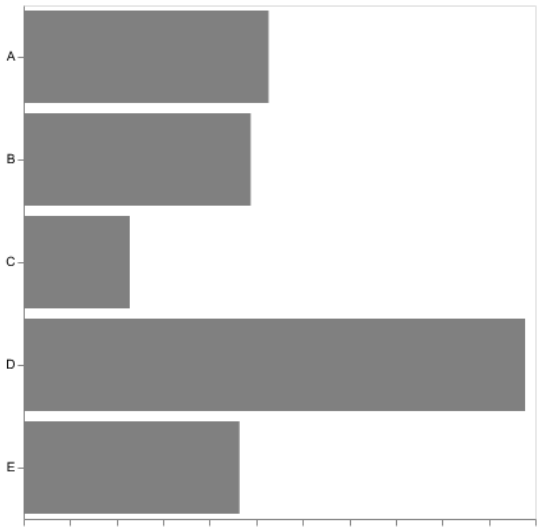

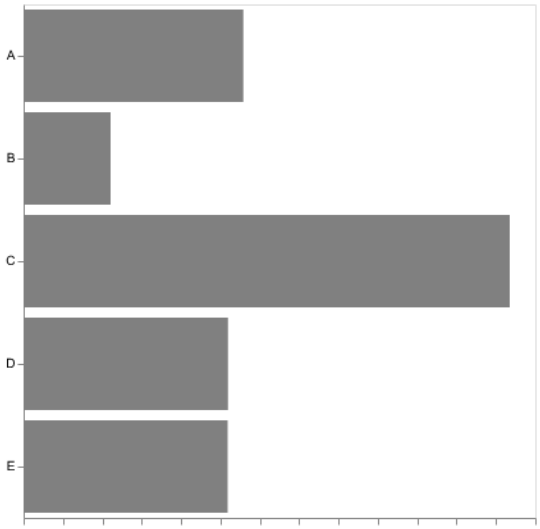

EncQA Question: which bar is the shortest?

Formatted Text Prompt: Answer using only a single word or letter from the options provided.
which bar is the shortest?
Options: C, B, D, A

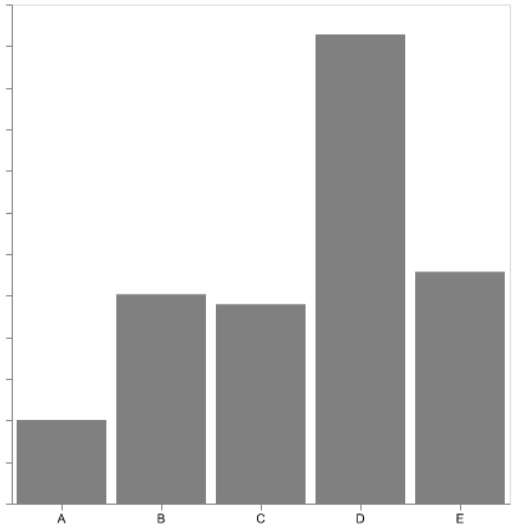

EncQA Question: which bar is the shortest?

Formatted Text Prompt: Answer using only a single word or letter from the options provided.
which bar is the shortest?
Options: A, E, C, B

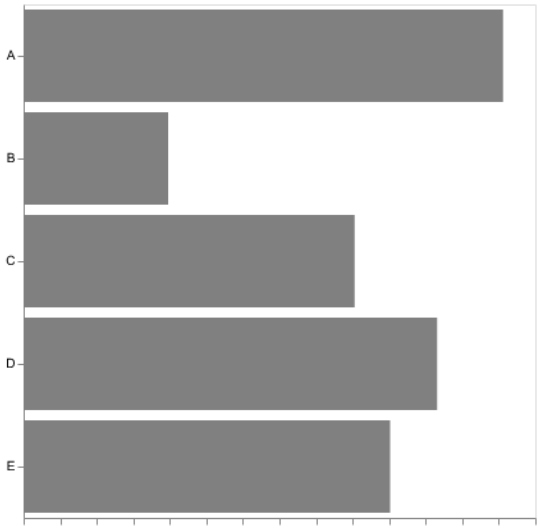

EncQA Question: which bar is the shortest?

Formatted Text Prompt: Answer using only a single word or letter from the options provided.
which bar is the shortest?
Options: B, C, E, A

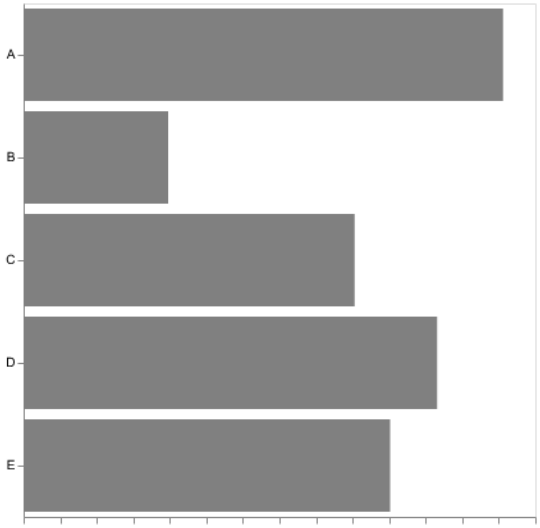

EncQA Question: which bar is the shortest?

Formatted Text Prompt: Answer using only a single word or letter from the options provided.
which bar is the shortest?
Options: D, E, C, B

EncQA Question: which bar is the longest?

Formatted Text Prompt: Answer using only a single word or letter from the options provided.
which bar is the longest?
Options: A, D, B, E

**Task:find_anomaly Encoding:color_nominal**

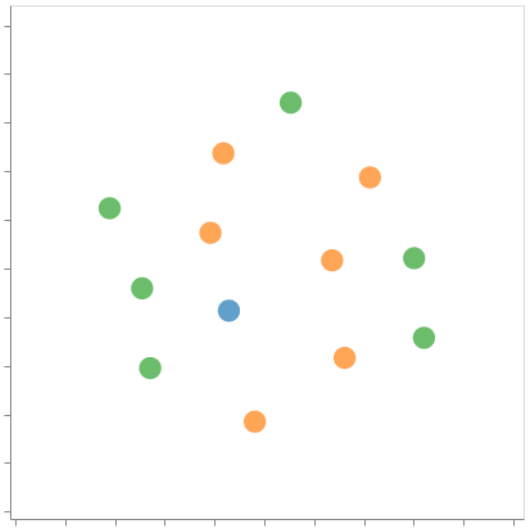

EncQA Question: which color is an outlier relative to the rest in terms of the number of observations?

Formatted Text Prompt: Answer using only a single word or letter from the options provided.
which color is an outlier relative to the rest in terms of the number of observations?
Options: Green, Orange, Blue

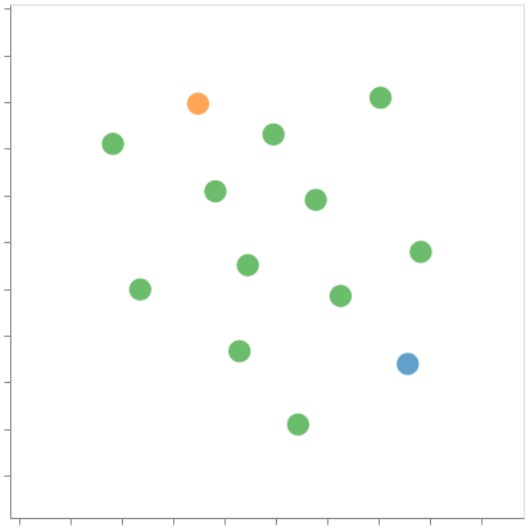

EncQA Question: which color is an outlier relative to the rest in terms of the number of observations?

Formatted Text Prompt: Answer using only a single word or letter from the options provided.
which color is an outlier relative to the rest in terms of the number of observations?
Options: Blue, Green, Orange

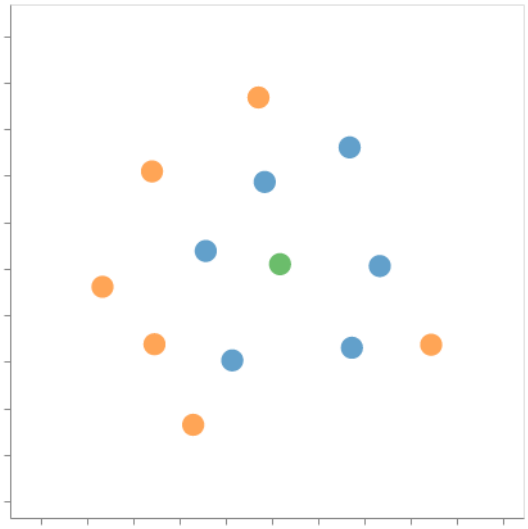

EncQA Question: which color is an outlier relative to the rest in terms of the number of observations?

Formatted Text Prompt: Answer using only a single word or letter from the options provided.
which color is an outlier relative to the rest in terms of the number of observations?
Options: Orange, Blue, Green

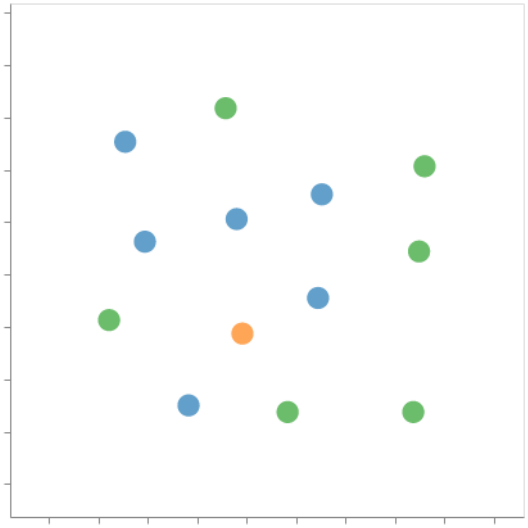

EncQA Question: which color is an outlier relative to the rest in terms of the number of observations?

Formatted Text Prompt: Answer using only a single word or letter from the options provided.
which color is an outlier relative to the rest in terms of the number of observations?
Options: Orange, Green, Blue

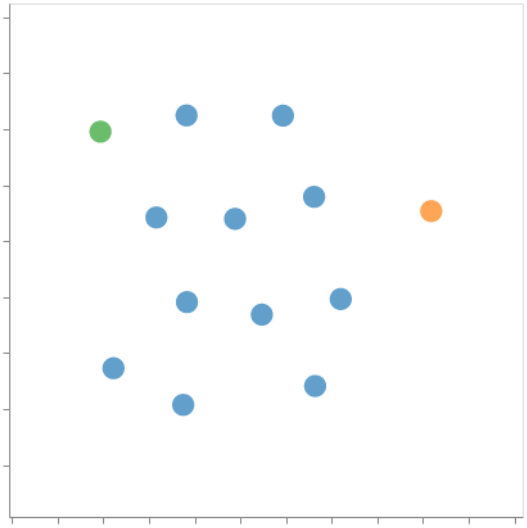

EncQA Question: which color is an outlier relative to the rest in terms of the number of observations?

Formatted Text Prompt: Answer using only a single word or letter from the options provided.
which color is an outlier relative to the rest in terms of the number of observations?
Options: Green, Blue, Orange

## Task:find_anomaly Encoding:color_quantitative

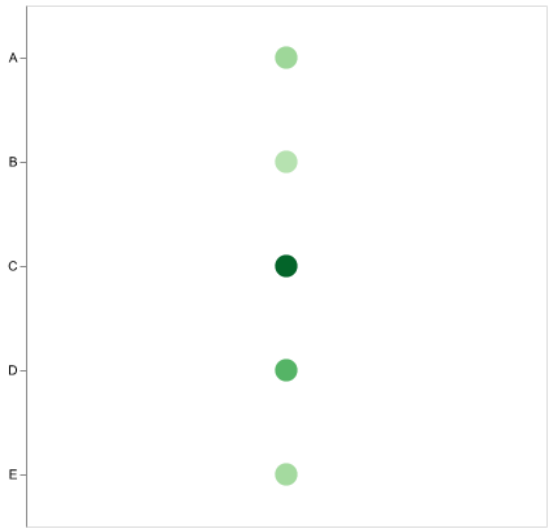


EncQA Question: which circle is an outlier relative to the rest in terms of color lightness?

Formatted Text Prompt: Answer using only a single word or letter from the options provided.
which circle is an outlier relative to the rest in terms of color lightness?
Options: B, A, C, D

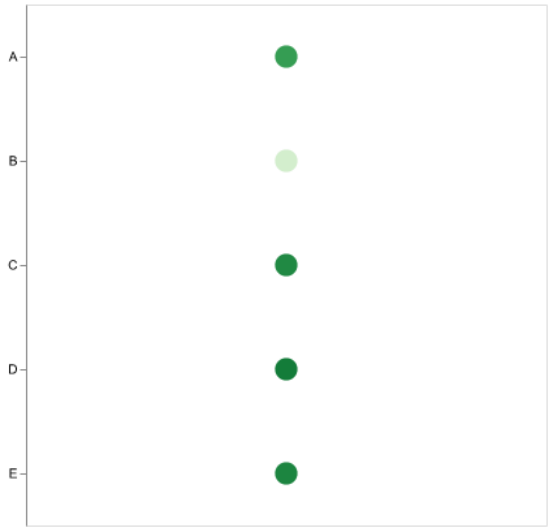


EncQA Question: which circle is an outlier relative to the rest in terms of color lightness?

Formatted Text Prompt: Answer using only a single word or letter from the options provided.
which circle is an outlier relative to the rest in terms of color lightness?
Options: D, C, B, E

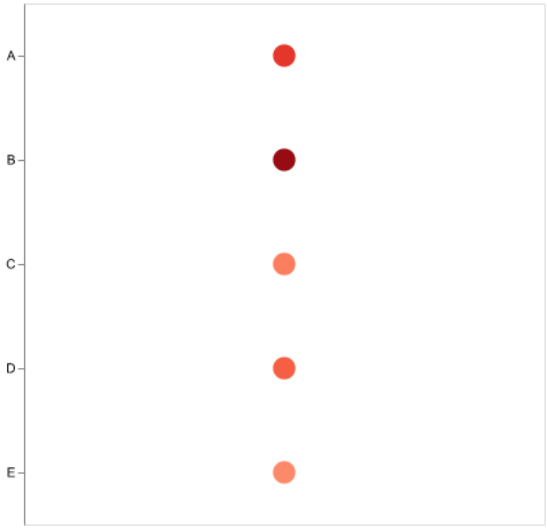


EncQA Question: which circle is an outlier relative to the rest in terms of color lightness?

Formatted Text Prompt: Answer using only a single word or letter from the options provided.
which circle is an outlier relative to the rest in terms of color lightness?
Options: C, A, B, E

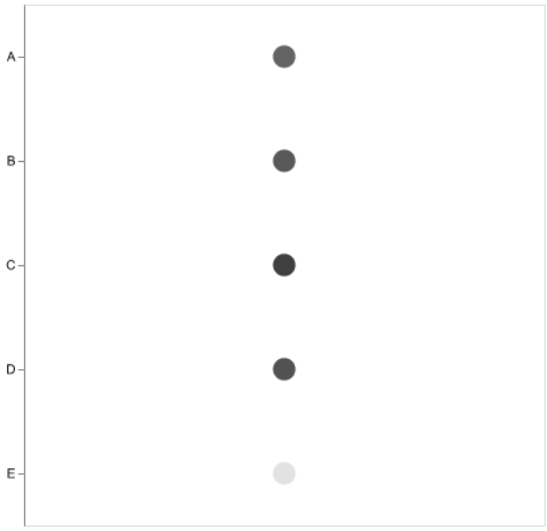


EncQA Question: which circle is an outlier relative to the rest in terms of color lightness?

Formatted Text Prompt: Answer using only a single word or letter from the options provided.
which circle is an outlier relative to the rest in terms of color lightness?
Options: C, D, B, E

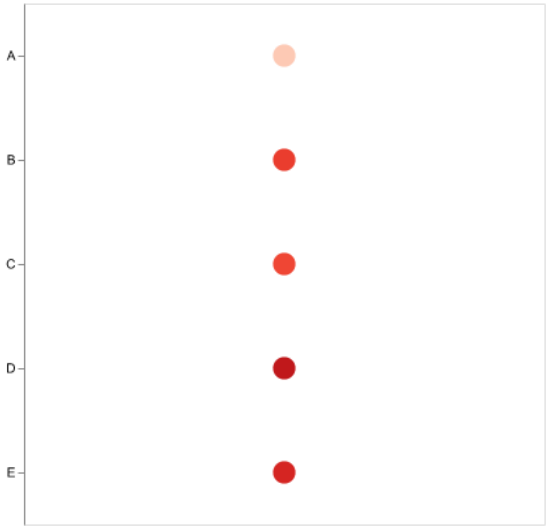


EncQA Question: which circle is an outlier relative to the rest in terms of color lightness?

Formatted Text Prompt: Answer using only a single word or letter from the options provided.
which circle is an outlier relative to the rest in terms of color lightness?
Options: C, B, A, E

## Task:find_anomaly Encoding:position

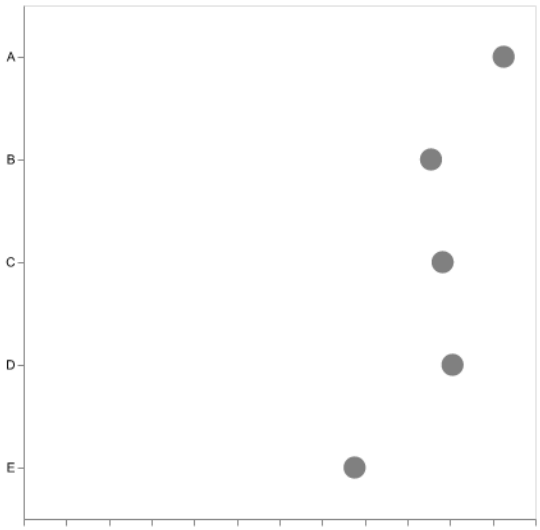


EncQA Question: which circle is an outlier relative to the rest in terms of position?

Formatted Text Prompt: Answer using only a single word or letter from the options provided.
which circle is an outlier relative to the rest in terms of position?
Options: D, B, E, C

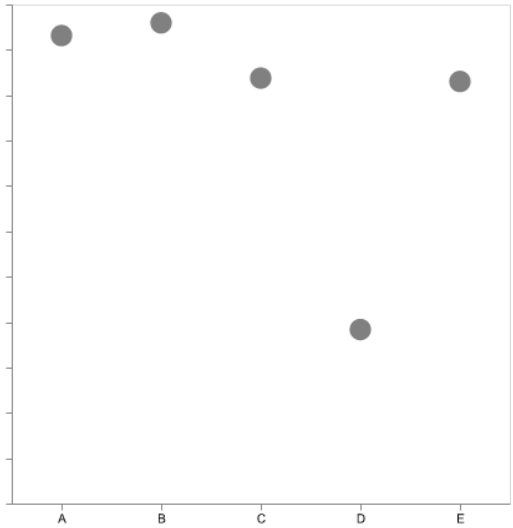


EncQA Question: which circle is an outlier relative to the rest in terms of position?

Formatted Text Prompt: Answer using only a single word or letter from the options provided.
which circle is an outlier relative to the rest in terms of position?
Options: B, A, C, D

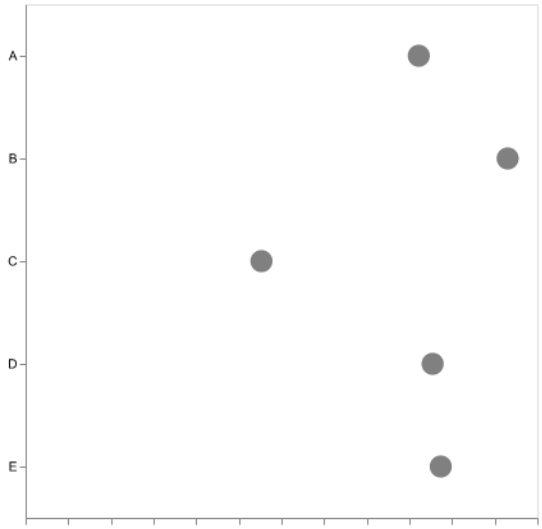


EncQA Question: which circle is an outlier relative to the rest in terms of position?

Formatted Text Prompt: Answer using only a single word or letter from the options provided.
which circle is an outlier relative to the rest in terms of position?
Options: D, C, A, E

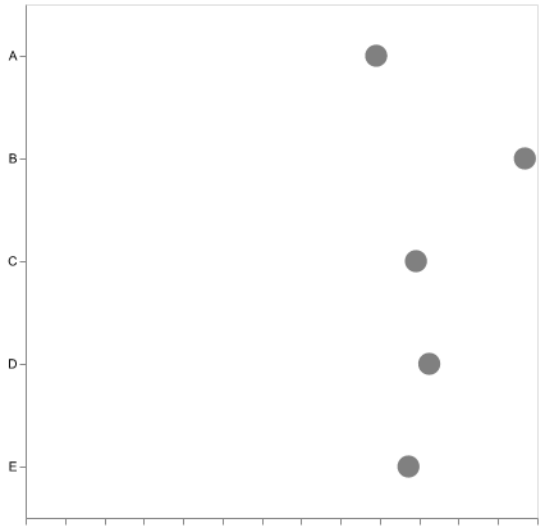


EncQA Question: which circle is an outlier relative to the rest in terms of position?

Formatted Text Prompt: Answer using only a single word or letter from the options provided.
which circle is an outlier relative to the rest in terms of position?
Options: B, A, E, C

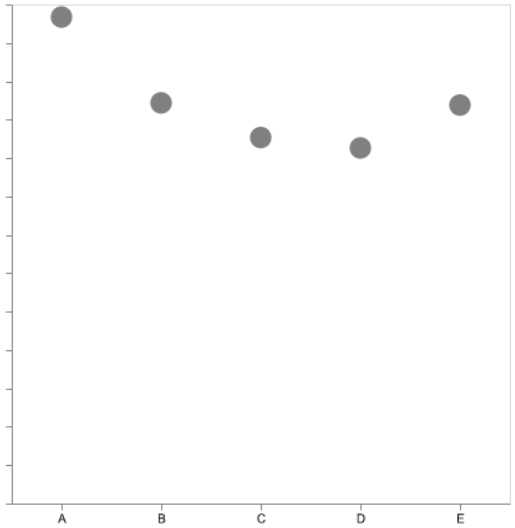


EncQA Question: which circle is an outlier relative to the rest in terms of position?

Formatted Text Prompt: Answer using only a single word or letter from the options provided.
which circle is an outlier relative to the rest in terms of position?
Options: B, E, C, A

## Task:find_anomaly Encoding:area

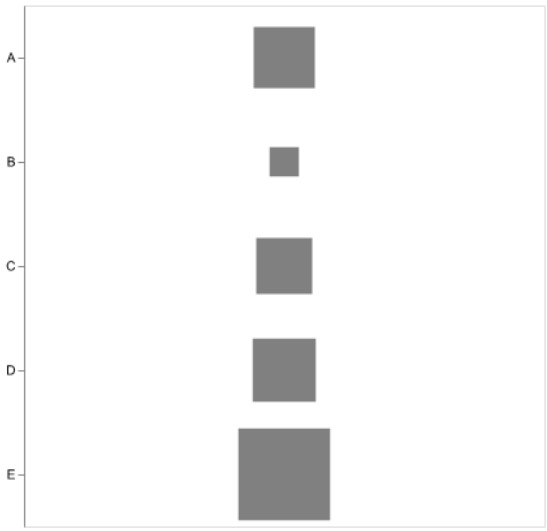


EncQA Question: which square is an outlier relative to the rest in terms of area?

Formatted Text Prompt: Answer using only a single word or letter from the options provided.
which square is an outlier relative to the rest in terms of area?
Options: B, E, A, D

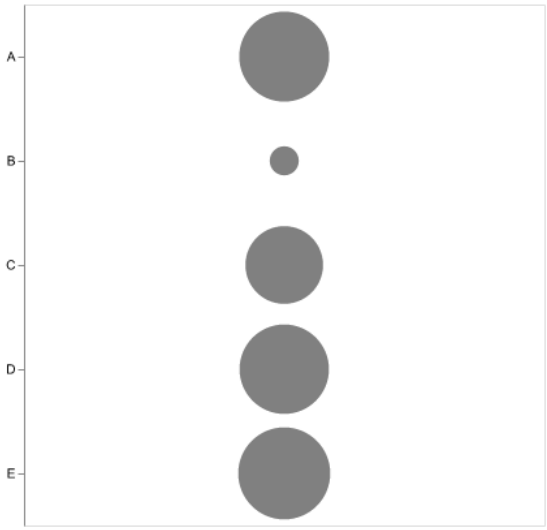


EncQA Question: which circle is an outlier relative to the rest in terms of area?

Formatted Text Prompt: Answer using only a single word or letter from the options provided.
which circle is an outlier relative to the rest in terms of area?
Options: C, B, A, E

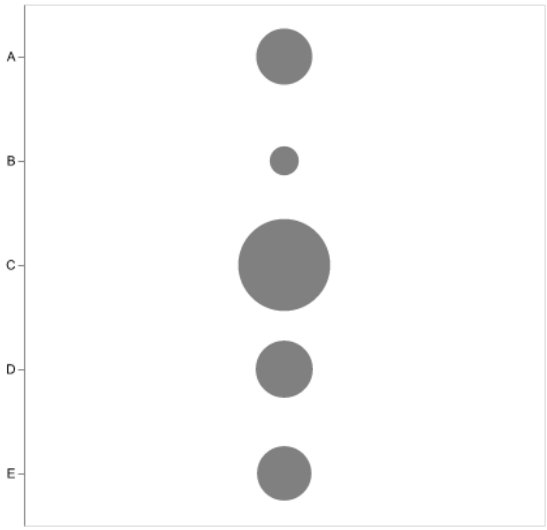


EncQA Question: which circle is an outlier relative to the rest in terms of area?

Formatted Text Prompt: Answer using only a single word or letter from the options provided.
which circle is an outlier relative to the rest in terms of area?
Options: E, A, B, C

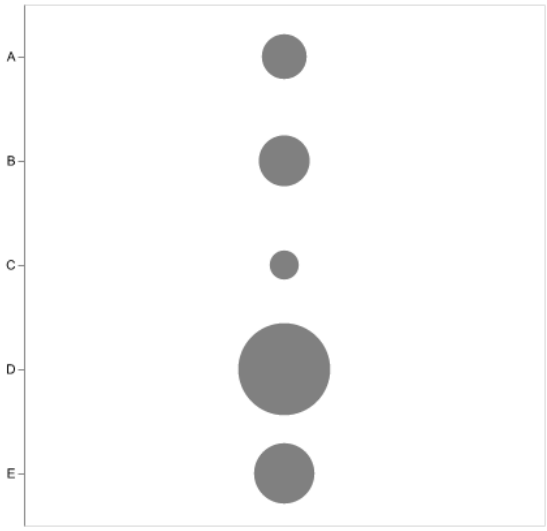


EncQA Question: which circle is an outlier relative to the rest in terms of area?

Formatted Text Prompt: Answer using only a single word or letter from the options provided.
which circle is an outlier relative to the rest in terms of area?
Options: E, D, A, C

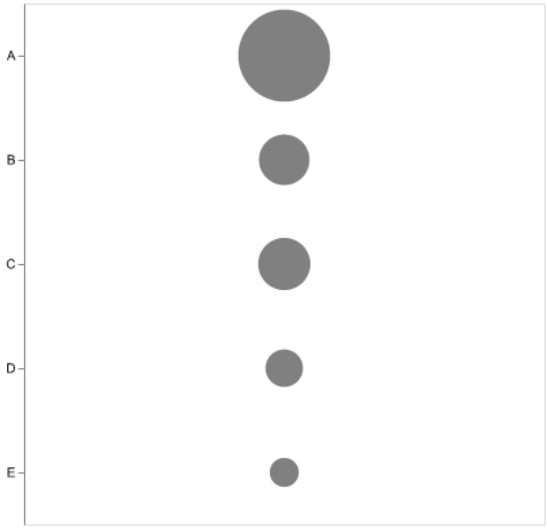


EncQA Question: which circle is an outlier relative to the rest in terms of area?

Formatted Text Prompt: Answer using only a single word or letter from the options provided.
which circle is an outlier relative to the rest in terms of area?
Options: B, C, A, E

**Task:find_anomaly Encoding:shape**

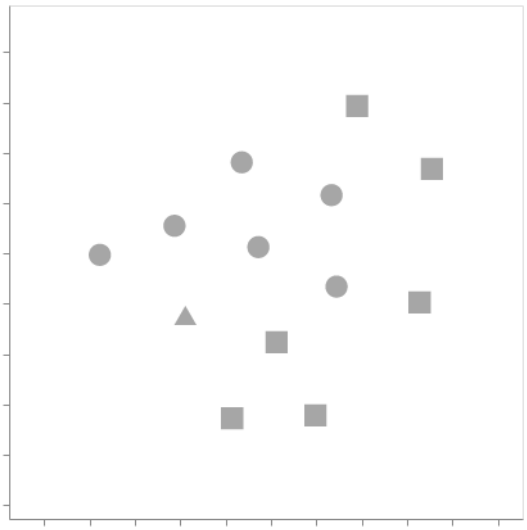

EncQA Question: which shape is an outlier relative to the rest in terms of the number of observations?

Formatted Text Prompt: Answer using only a single word or letter from the options provided.
which shape is an outlier relative to the rest in terms of the number of observations?
Options: triangle, square, circle

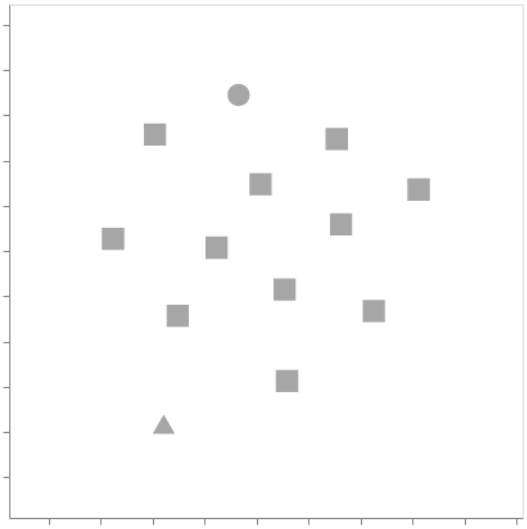

EncQA Question: which shape is an outlier relative to the rest in terms of the number of observations?

Formatted Text Prompt: Answer using only a single word or letter from the options provided.
which shape is an outlier relative to the rest in terms of the number of observations?
Options: square, circle, triangle

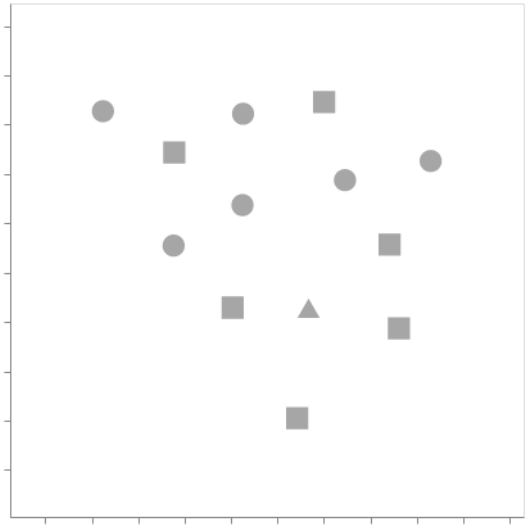

EncQA Question: which shape is an outlier relative to the rest in terms of the number of observations?

Formatted Text Prompt: Answer using only a single word or letter from the options provided.
which shape is an outlier relative to the rest in terms of the number of observations?
Options: square, circle, triangle

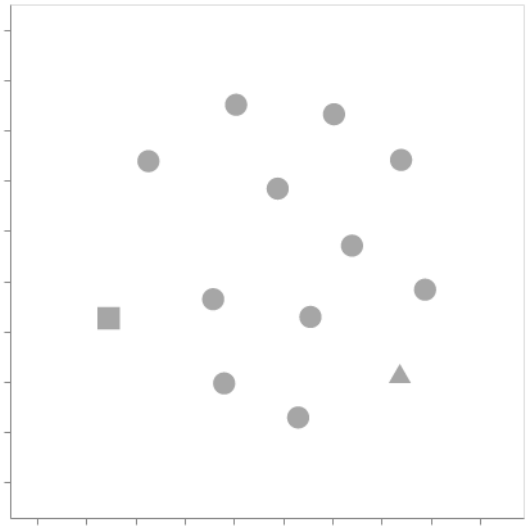

EncQA Question: which shape is an outlier relative to the rest in terms of the number of observations?

Formatted Text Prompt: Answer using only a single word or letter from the options provided.

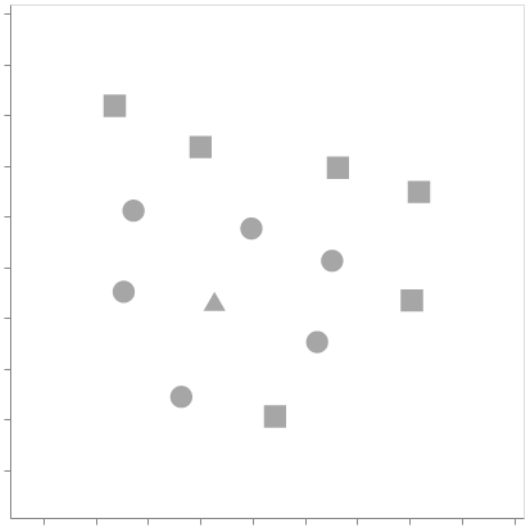

which shape is an outlier relative to the rest in terms of the number of observations?
Options: triangle, square, circle

EncQA Question: which shape is an outlier relative to the rest in terms of the number of observations?

Formatted Text Prompt: Answer using only a single word or letter from the options provided.

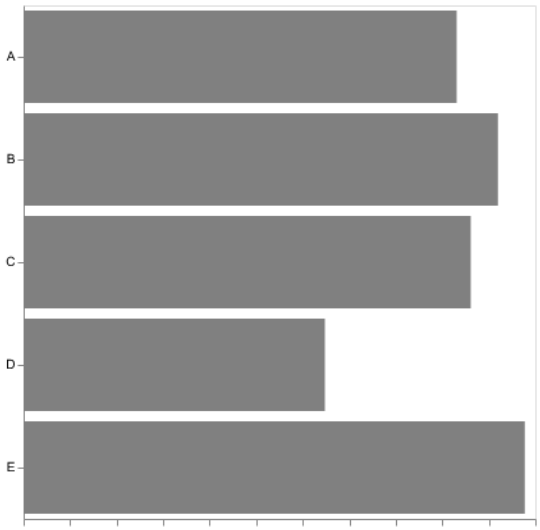

which shape is an outlier relative to the rest in terms of the number of observations?
Options: square, triangle, circle

## Task:find_anomaly Encoding:length

EncQA Question: which bar is an outlier relative to the rest in terms of length?

Formatted Text Prompt: Answer using only a single word or letter from the options provided.

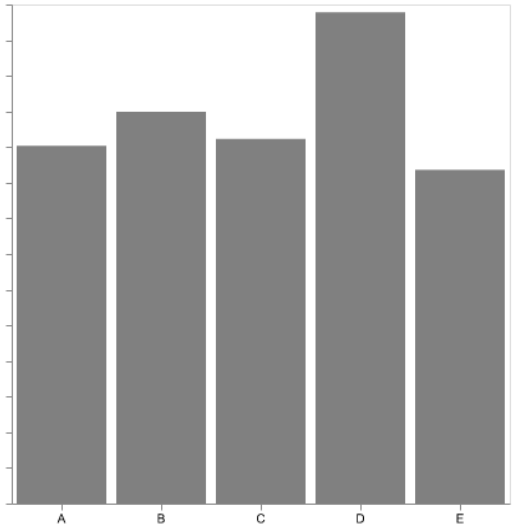

which bar is an outlier relative to the rest in terms of length?
Options: B, E, A, D

EncQA Question: which bar is an outlier relative to the rest in terms of length?

Formatted Text Prompt: Answer using only a single word or letter from the options provided.

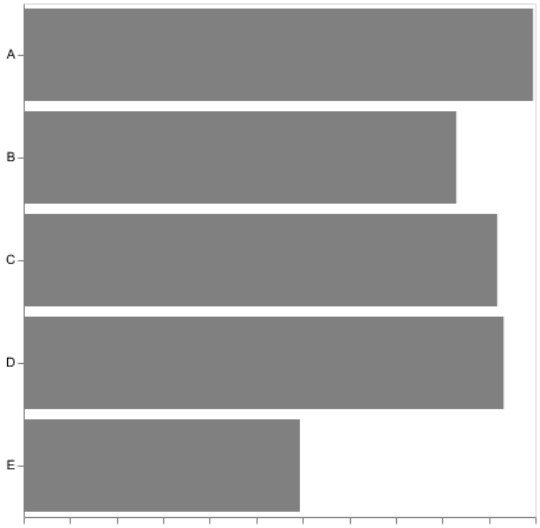

which bar is an outlier relative to the rest in terms of length?
Options: E, B, D, C

EncQA Question: which bar is an outlier relative to the rest in terms of length?

Formatted Text Prompt: Answer using only a single word or letter from the options provided.

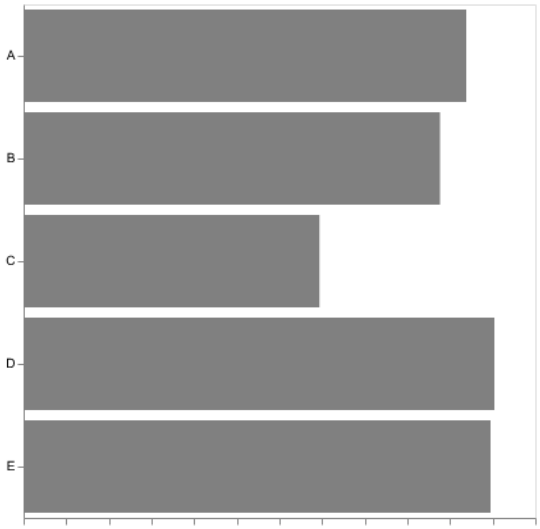

which bar is an outlier relative to the rest in terms of length?
Options: B, D, A, E

EncQA Question: which bar is an outlier relative to the rest in terms of length?

Formatted Text Prompt: Answer using only a single word or letter from the options provided.

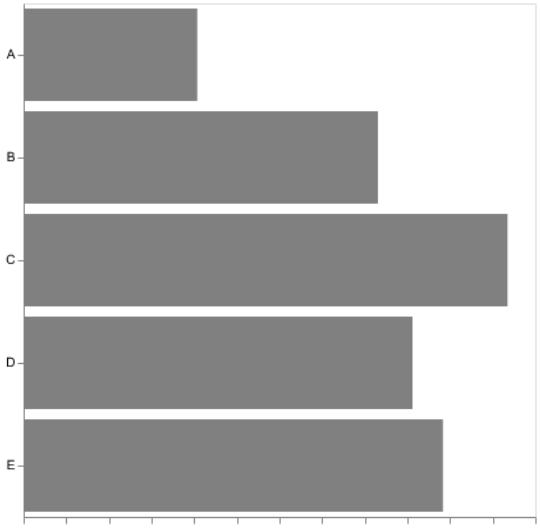

which bar is an outlier relative to the rest in terms of length?
Options: C, D, E, A

EncQA Question: which bar is an outlier relative to the rest in terms of length?

Formatted Text Prompt: Answer using only a single word or letter from the options provided.
which bar is an outlier relative to the rest in terms of length?
Options: A, E, D, B

**Task:filter_values Encoding:color_nominal**

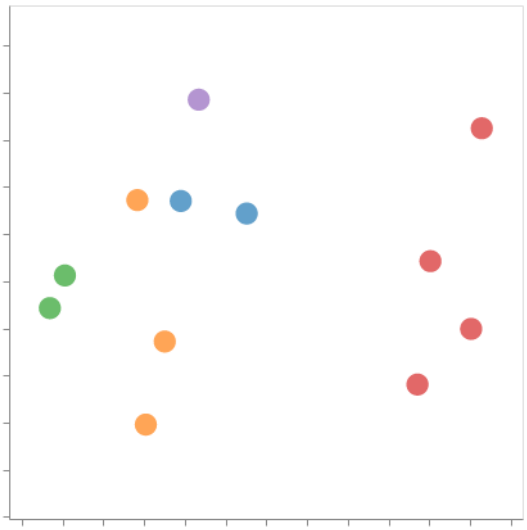

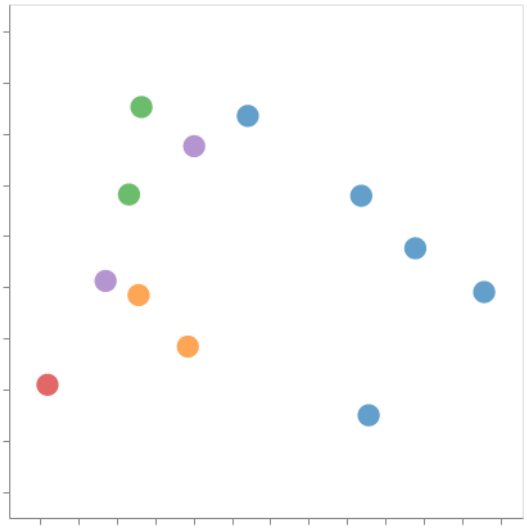

EncQA Question: Which color(s) have more than 3 observations?

Formatted Text Prompt: Answer choosing only from the options provided, your answer should be just a simple comma separated list.
Which color(s) have more than 3 observations?
Options: Orange, Green, Purple, Red, Blue

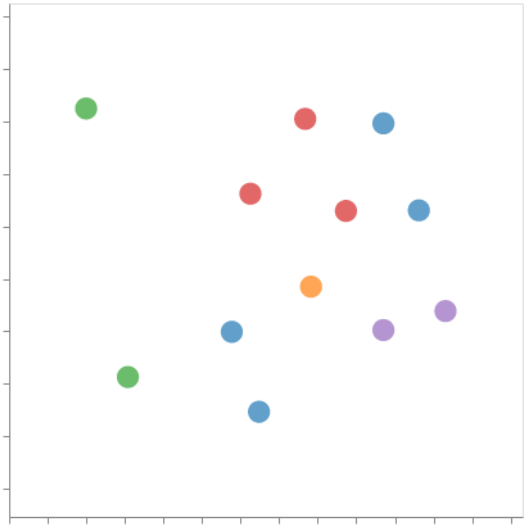

EncQA Question: Which color(s) have more than 2 observations?

Formatted Text Prompt: Answer choosing only from the options provided, your answer should be just a simple comma separated list.
Which color(s) have more than 2 observations?
Options: Blue, Green, Red, Orange, Purple

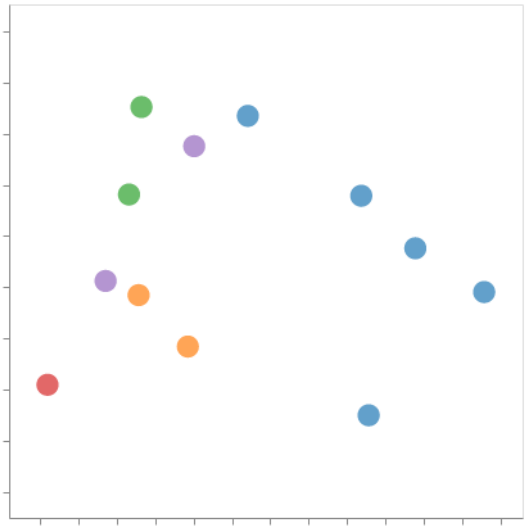

EncQA Question: Which color(s) have fewer than 3 observations?

Formatted Text Prompt: Answer choosing only from the options provided, your answer should be just a simple comma separated list.
Which color(s) have fewer than 3 observations?
Options: Purple, Red, Green, Blue, Orange

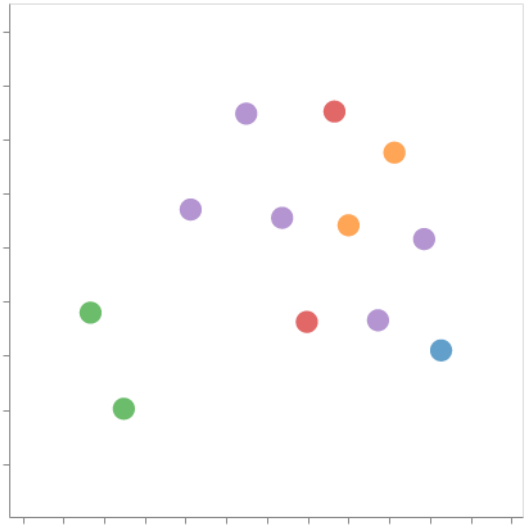

EncQA Question: Which color(s) have fewer than 2 observations?

Formatted Text Prompt: Answer choosing only from the options provided, your answer should be just a simple comma separated list.
Which color(s) have fewer than 2 observations?
Options: Red, Green, Blue, Purple, Orange

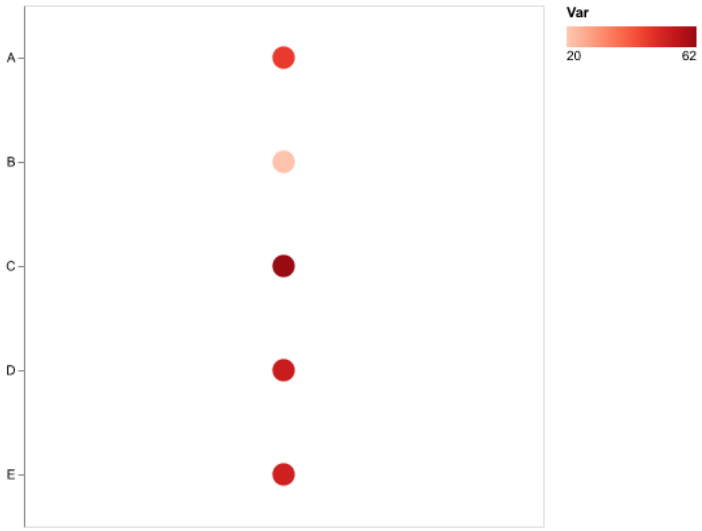

EncQA Question: Which color(s) have fewer than 2 observations?

Formatted Text Prompt: Answer choosing only from the options provided, your answer should be just a simple comma separated list.
Which color(s) have fewer than 2 observations?
Options: Orange, Purple, Green, Blue, Red

## Task:filter_values Encoding:color_quantitative

EncQA Question: Which circle(s) have a value of Var greater than 57?

Formatted Text Prompt: Answer choosing only from the options provided, your answer should be just a simple comma separated list.
Which circle(s) have a value of Var greater than 57?
Options: B, C, A, E, D

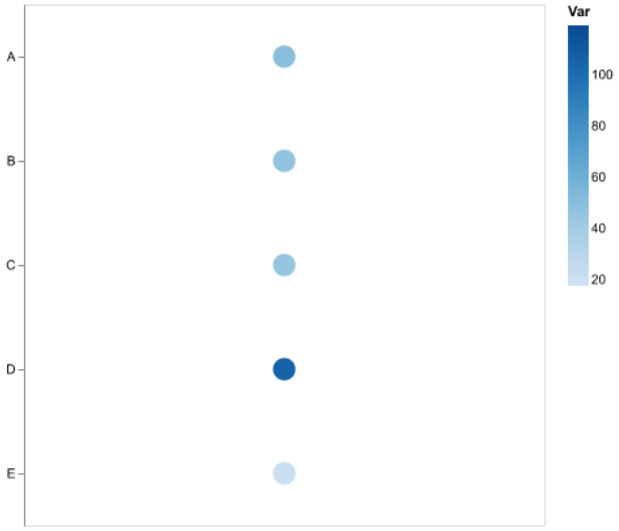


EncQA Question: Which circle(s) have a value of Var greater than 78?

Formatted Text Prompt: Answer choosing only from the options provided, your answer should be just a simple comma separated list.
Which circle(s) have a value of Var greater than 78?
Options: C, E, A, B, D

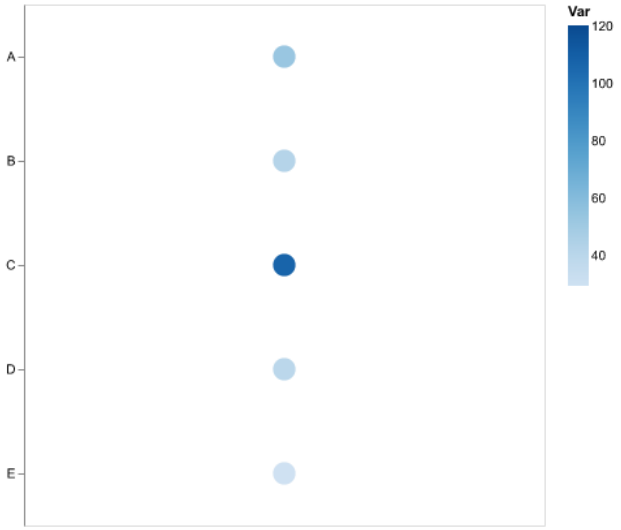


EncQA Question: Which circle(s) have a value of Var greater than 35?

Formatted Text Prompt: Answer choosing only from the options provided, your answer should be just a simple comma separated list.
Which circle(s) have a value of Var greater than 35?
Options: A, B, D, E, C

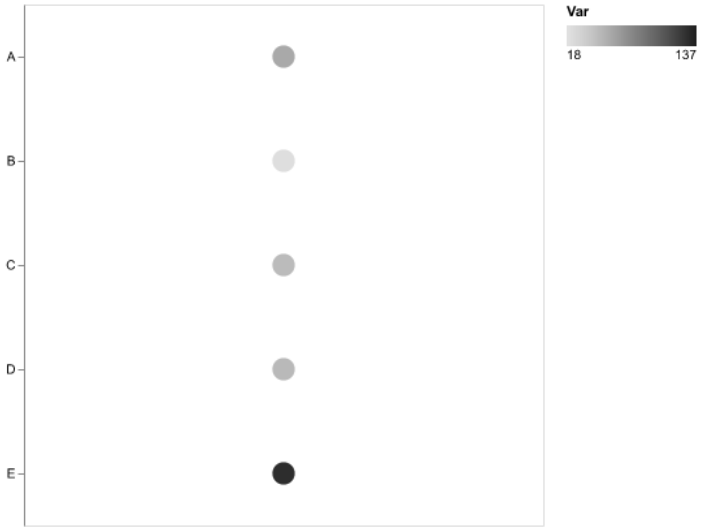


EncQA Question: Which circle(s) have a value of Var less than 35?

Formatted Text Prompt: Answer choosing only from the options provided, your answer should be just a simple comma separated list.
Which circle(s) have a value of Var less than 35?
Options: C, D, B, A, E

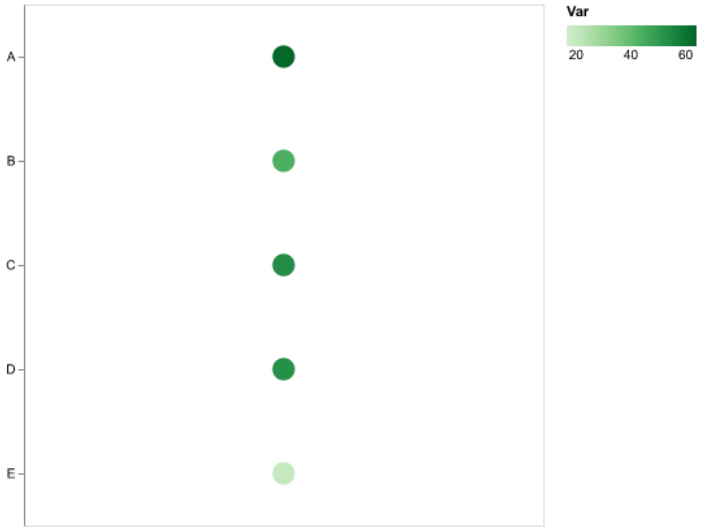


EncQA Question: Which circle(s) have a value of Var less than 32?

Formatted Text Prompt: Answer choosing only from the options provided, your answer should be just a simple comma separated list.
Which circle(s) have a value of Var less than 32?
Options: B, C, D, E, A

## Task:filter_values Encoding:position

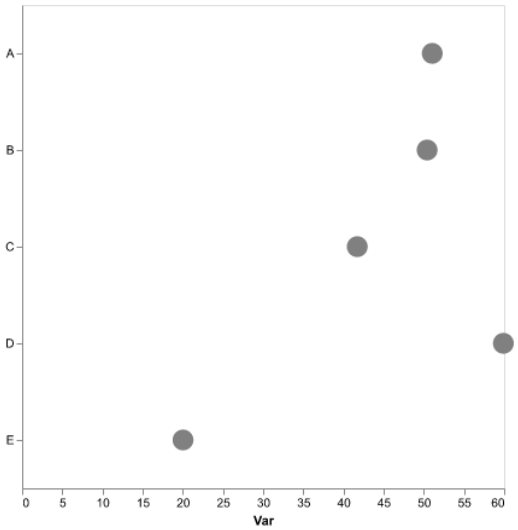


EncQA Question: Which circle(s) have a value of Var greater than 55?

Formatted Text Prompt: Answer choosing only from the options provided, your answer should be just a simple comma separated list.
Which circle(s) have a value of Var greater than 55?
Options: D, B, C, E, A

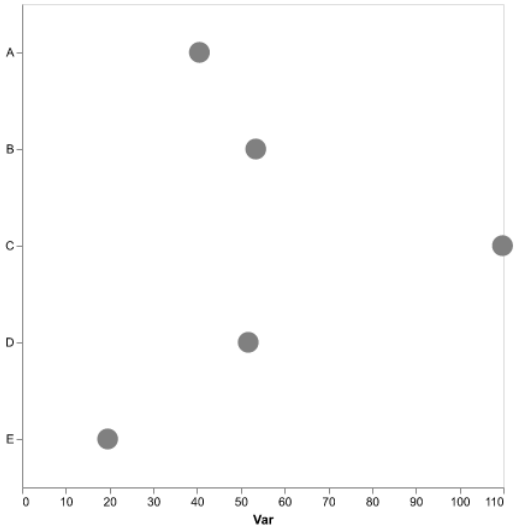


EncQA Question: Which circle(s) have a value of Var less than 82?

Formatted Text Prompt: Answer choosing only from the options provided, your answer should be just a simple comma separated list.
Which circle(s) have a value of Var less than 82?
Options: E, A, D, C, B

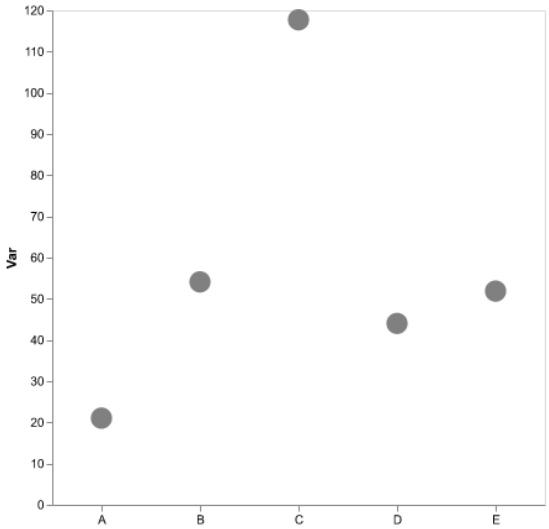


EncQA Question: Which circle(s) have a value of Var less than 33?

Formatted Text Prompt: Answer choosing only from the options provided, your answer should be just a simple comma separated list.
Which circle(s) have a value of Var less than 33?
Options: A, B, D, E, C

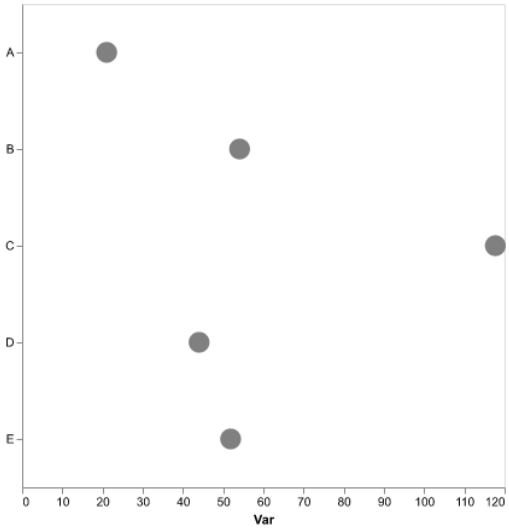


EncQA Question: Which circle(s) have a value of Var greater than 86?

Formatted Text Prompt: Answer choosing only from the options provided, your answer should be just a simple comma separated list.
Which circle(s) have a value of Var greater than 86?
Options: A, E, B, C, D

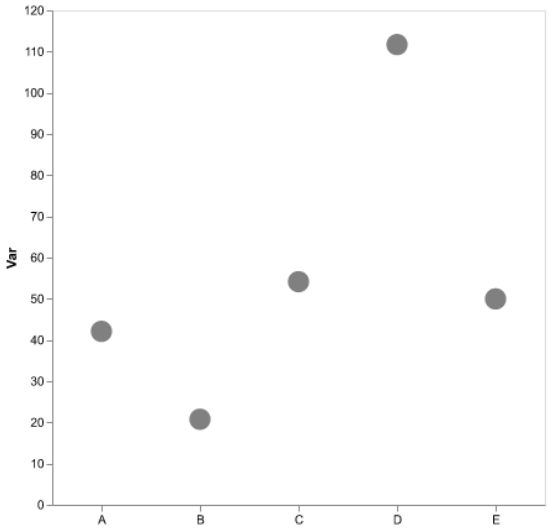


EncQA Question: Which circle(s) have a value of Var greater than 31?

Formatted Text Prompt: Answer choosing only from the options provided, your answer should be just a simple comma separated list.
Which circle(s) have a value of Var greater than 31?
Options: C, A, D, E, B

## Task:filter_values Encoding:area

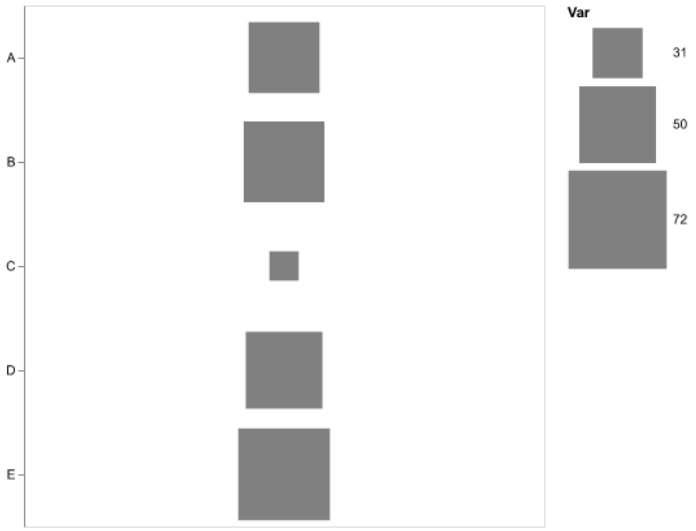


EncQA Question: Which square(s) have a value of Var greater than 33?

Formatted Text Prompt: Answer choosing only from the options provided, your answer should be just a simple comma separated list.
Which square(s) have a value of Var greater than 33?
Options: A, E, C, D, B

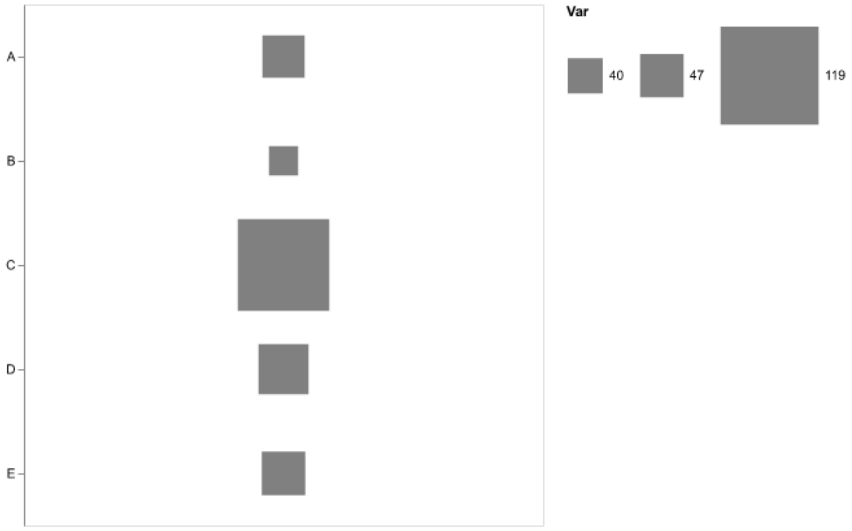


EncQA Question: Which square(s) have a value of Var less than 41?

Formatted Text Prompt: Answer choosing only from the options provided, your answer should be just a simple comma separated list.
Which square(s) have a value of Var less than 41?
Options: D, A, B, E, C

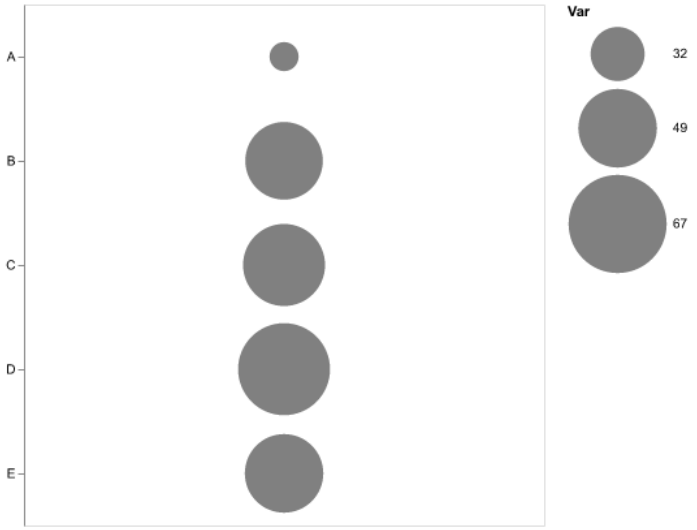


EncQA Question: Which circle(s) have a value of Var less than 35?

Formatted Text Prompt: Answer choosing only from the options provided, your answer should be just a simple comma separated list.
Which circle(s) have a value of Var less than 35?
Options: C, B, A, D, E

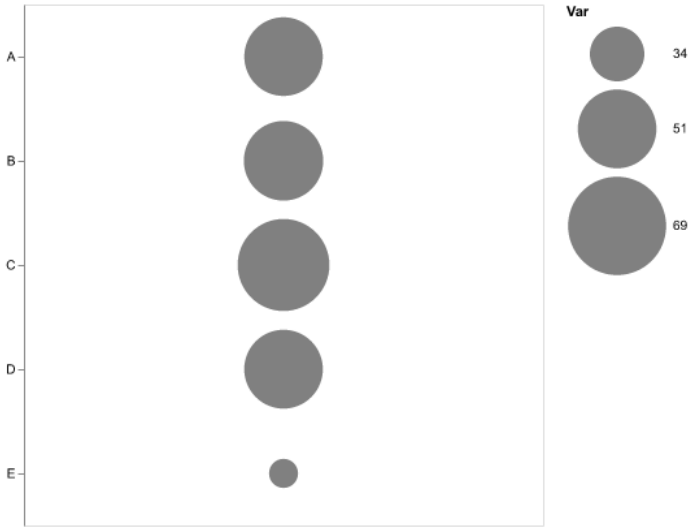


EncQA Question: Which circle(s) have a value of Var greater than 37?

Formatted Text Prompt: Answer choosing only from the options provided, your answer should be just a simple comma separated list.
Which circle(s) have a value of Var greater than 37?
Options: C, D, B, E, A

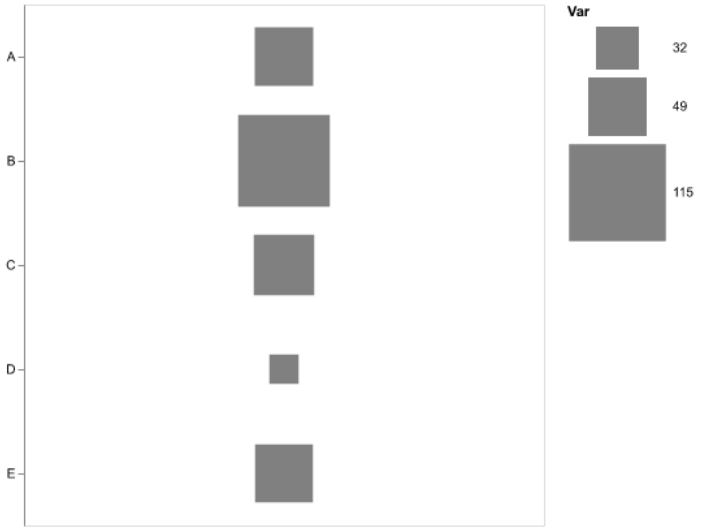


EncQA Question: Which square(s) have a value of Var greater than 35?

Formatted Text Prompt: Answer choosing only from the options provided, your answer should be just a simple comma separated list.
Which square(s) have a value of Var greater than 35?
Options: C, D, E, A, B

## Task:filter_values Encoding:shape

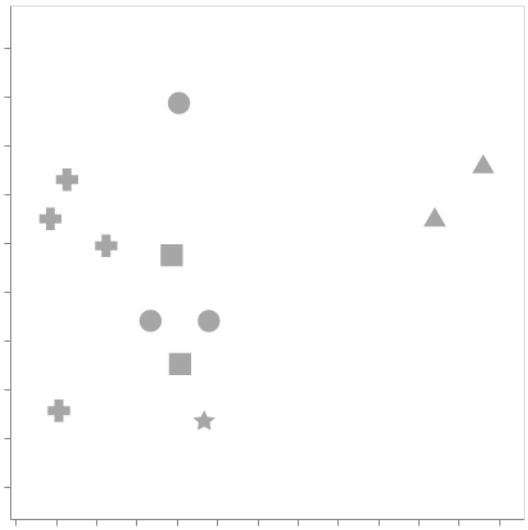

EncQA Question: Which shape(s) have more than 2 observations?

Formatted Text Prompt: Answer choosing only from the options provided, your answer should be just a simple comma separated list.
Which shape(s) have more than 2 observations?
Options: cross, circle, star, square, triangle

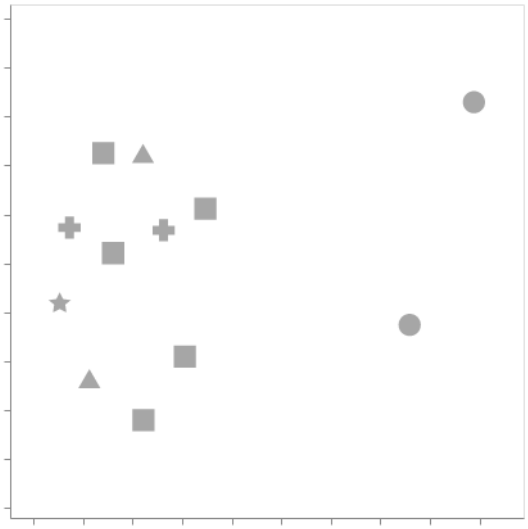

EncQA Question: Which shape(s) has fewer than 2 observations?

Formatted Text Prompt: Answer choosing only from the options provided, your answer should be just a simple comma separated list.
Which shape(s) has fewer than 2 observations?
Options: triangle, star, square, circle, cross

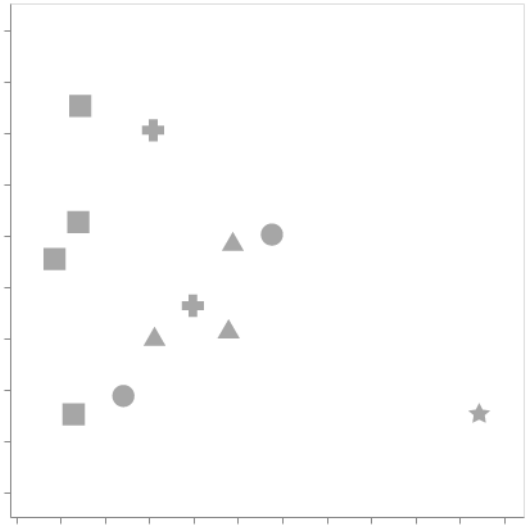

EncQA Question: Which shape(s) have more than 2 observations?

Formatted Text Prompt: Answer choosing only from the options provided, your answer should be just a simple comma separated list.
Which shape(s) have more than 2 observations?
Options: triangle, cross, circle, square, star

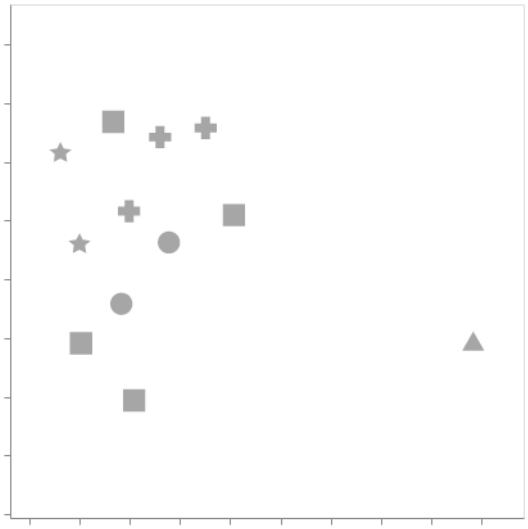

EncQA Question: Which shape(s) have more than 3 observations?

Formatted Text Prompt: Answer choosing only from the options provided, your answer should be just a simple comma separated list.

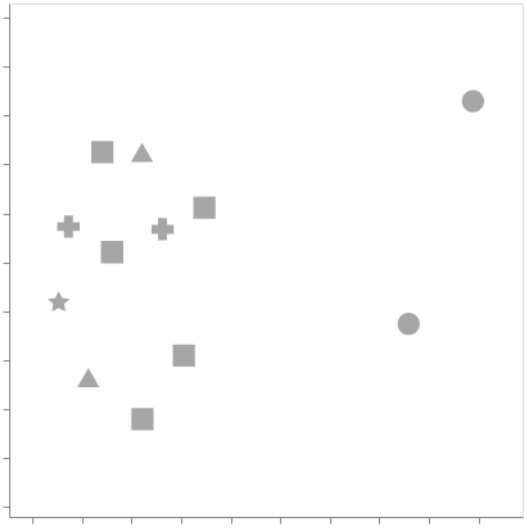

Which shape(s) have more than 3 observations?
Options: square, star, cross, triangle, circle

EncQA Question: Which shape(s) have more than 2 observations?

Formatted Text Prompt: Answer choosing only from the options provided, your answer should be just a simple comma separated list.
Which shape(s) have more than 2 observations?
Options: square, circle, cross, triangle, star

## Task:filter_values Encoding:length

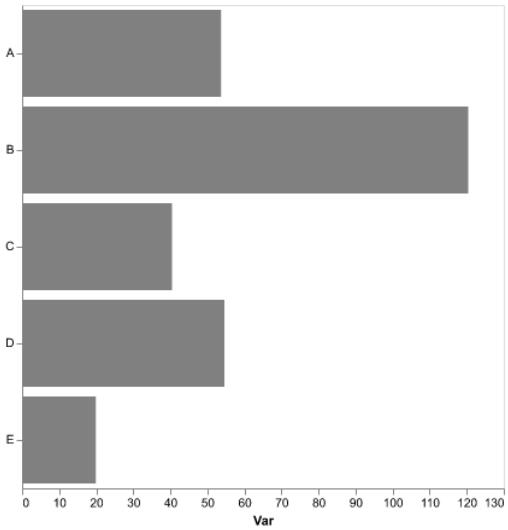


EncQA Question: Which bar(s) have a value of Var greater than 30?

Formatted Text Prompt: Answer choosing only from the options provided, your answer should be just a simple comma separated list.

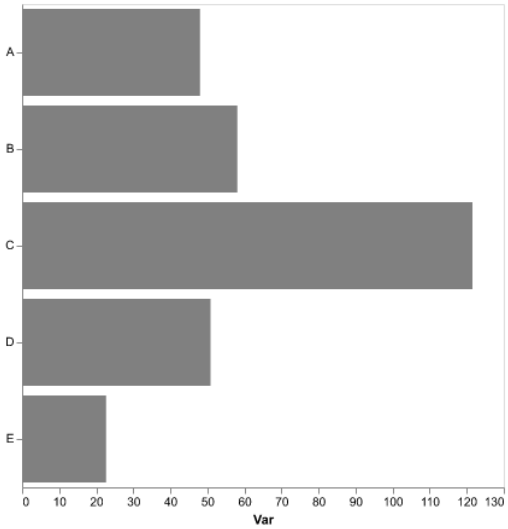

Which bar(s) have a value of Var greater than 30?
Options: C, D, E, B, A

EncQA Question: Which bar(s) have a value of Var less than 90?

Formatted Text Prompt: Answer choosing only from the options provided, your answer should be just a simple comma separated list.

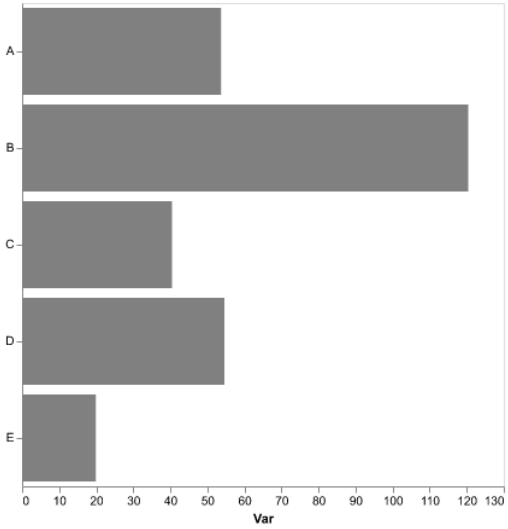

Which bar(s) have a value of Var less than 90?
Options: E, C, D, B, A

EncQA Question: Which bar(s) have a value of Var less than 88?

Formatted Text Prompt: Answer choosing only from the options provided, your answer should be just a simple comma separated list.

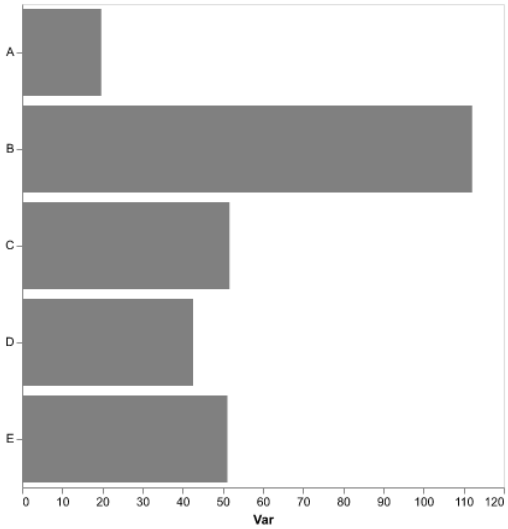

Which bar(s) have a value of Var less than 88?
Options: C, B, E, A, D

EncQA Question: Which bar(s) have a value of Var greater than 82?

Formatted Text Prompt: Answer choosing only from the options provided, your answer should be just a simple comma separated list.

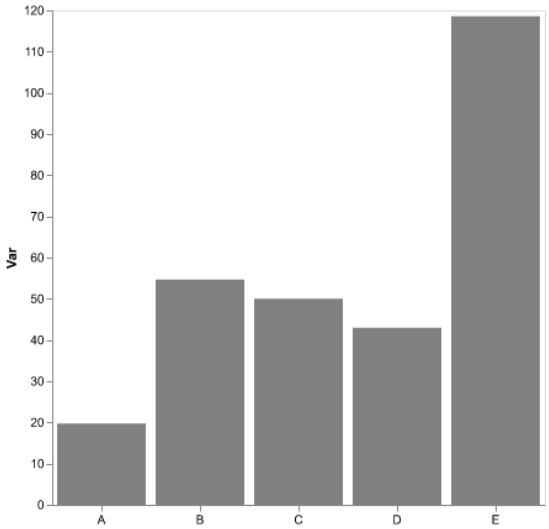

Which bar(s) have a value of Var greater than 82?
Options: A, D, B, C, E

EncQA Question: Which bar(s) have a value of Var less than 31?

Formatted Text Prompt: Answer choosing only from the options provided, your answer should be just a simple comma separated list.
Which bar(s) have a value of Var less than 31?
Options: C, A, D, B, E

## Task:correlate_values Encoding:color_quantitative

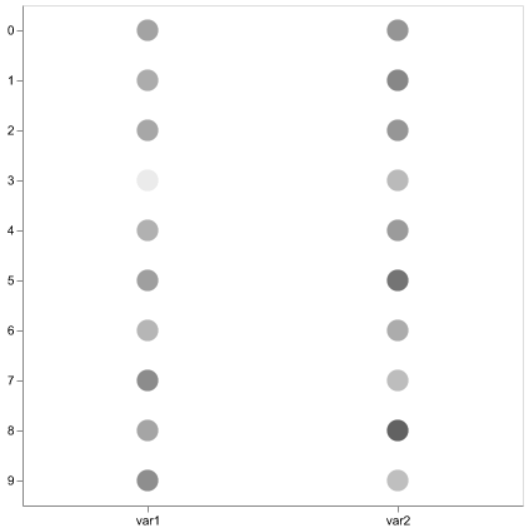


EncQA Question: Are the lightness of the circles for var1 and var2 correlated?

Formatted Text Prompt: Answer using only a single word or letter from the options provided.
Are the lightness of the circles for var1 and var2 correlated?
Options: yes, no

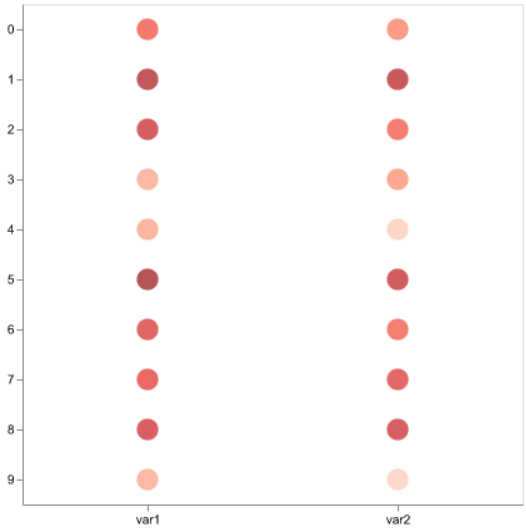


EncQA Question: Are the lightness of the circles for var1 and var2 correlated?

Formatted Text Prompt: Answer using only a single word or letter from the options provided.
Are the lightness of the circles for var1 and var2 correlated?
Options: yes, no

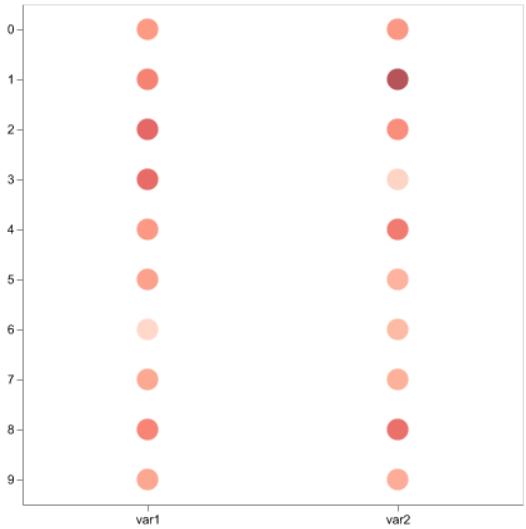


EncQA Question: Are the lightness of the circles for var1 and var2 correlated?

Formatted Text Prompt: Answer using only a single word or letter from the options provided.
Are the lightness of the circles for var1 and var2 correlated?
Options: no, yes

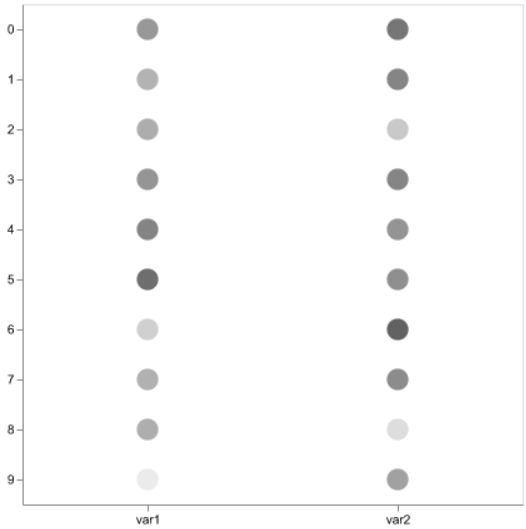


EncQA Question: Are the lightness of the circles for var1 and var2 correlated?

Formatted Text Prompt: Answer using only a single word or letter from the options provided.
Are the lightness of the circles for var1 and var2 correlated?
Options: yes, no

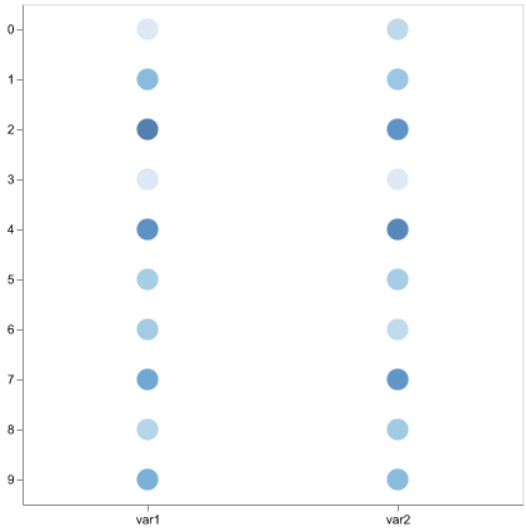


EncQA Question: Are the lightness of the circles for var1 and var2 correlated?

Formatted Text Prompt: Answer using only a single word or letter from the options provided.
Are the lightness of the circles for var1 and var2 correlated?
Options: yes, no

## Task:correlate_values Encoding:position

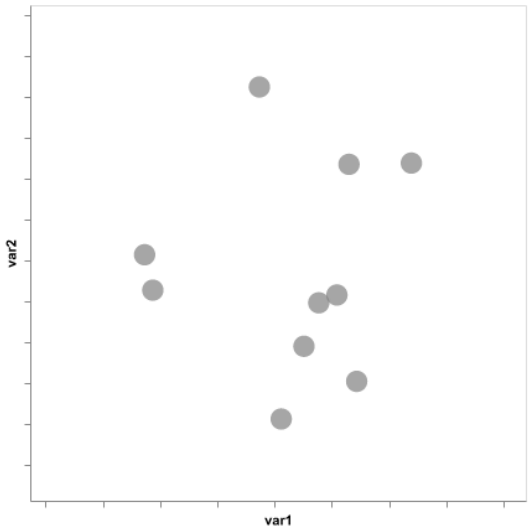

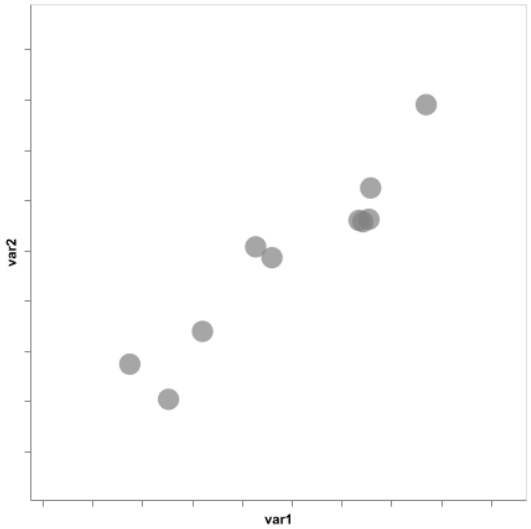

EncQA Question: Are var1 and var2 correlated?

Formatted Text Prompt: Answer using only a single word or letter from the options provided.
Are var1 and var2 correlated?
Options: yes, no

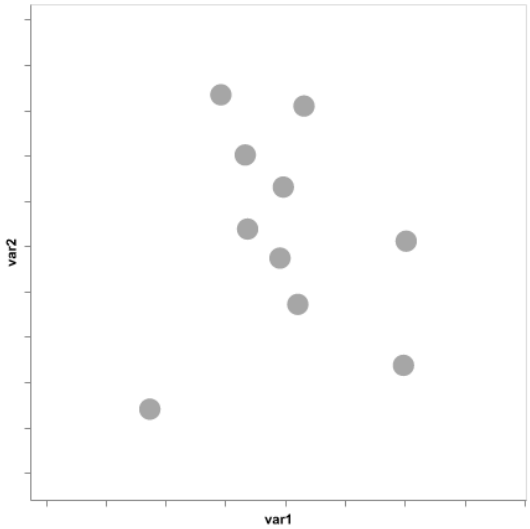

EncQA Question: Are var1 and var2 correlated?

Formatted Text Prompt: Answer using only a single word or letter from the options provided.
Are var1 and var2 correlated?
Options: yes, no

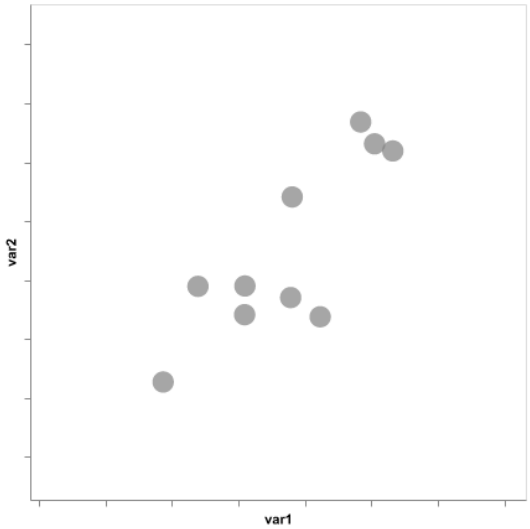

EncQA Question: Are var1 and var2 correlated?

Formatted Text Prompt: Answer using only a single word or letter from the options provided.
Are var1 and var2 correlated?
Options: no, yes

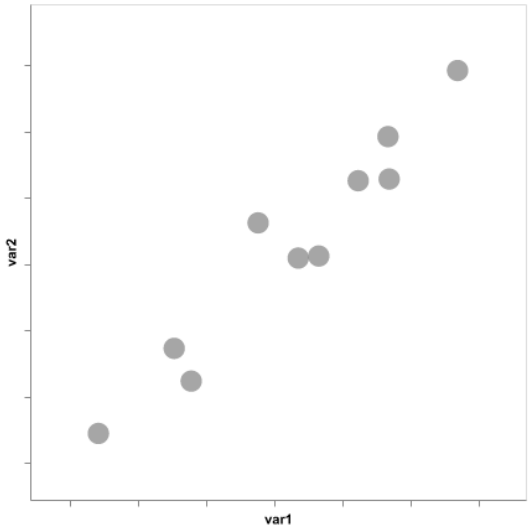

EncQA Question: Are var1 and var2 correlated?

Formatted Text Prompt: Answer using only a single word or letter from the options provided.
Are var1 and var2 correlated?
Options: no, yes

EncQA Question: Are var1 and var2 correlated?

Formatted Text Prompt: Answer using only a single word or letter from the options provided.
Are var1 and var2 correlated?
Options: no, yes

## Task:correlate_values Encoding:area

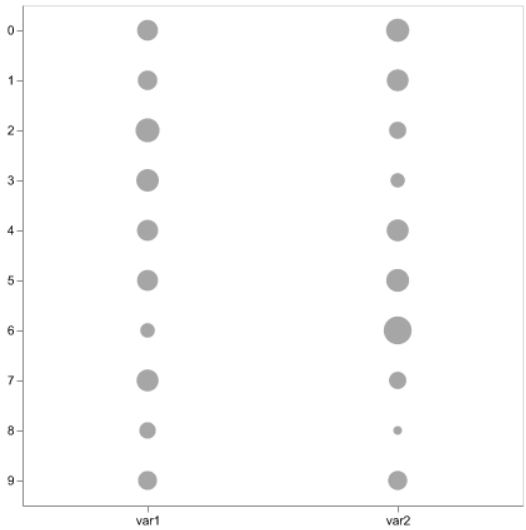

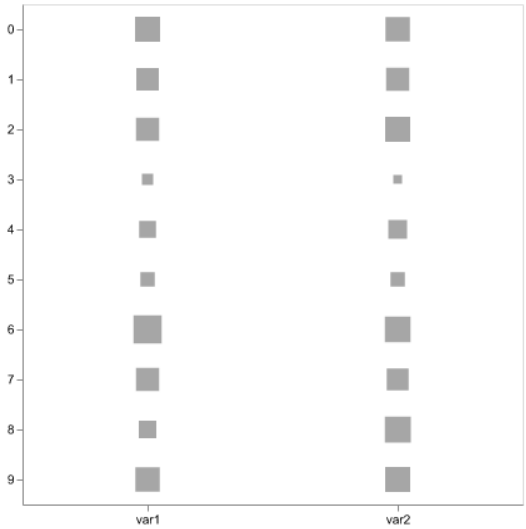

EncQA Question: Are the areas of the circles for var1 and var2 correlated?

Formatted Text Prompt: Answer using only a single word or letter from the options provided.
Are the areas of the circles for var1 and var2 correlated?
Options: yes, no

EncQA Question: Are the areas of the squares for var1 and var2 correlated?

Formatted Text Prompt: Answer using only a single word or letter from the options provided.
Are the areas of the squares for var1 and var2 correlated?
Options: no, yes

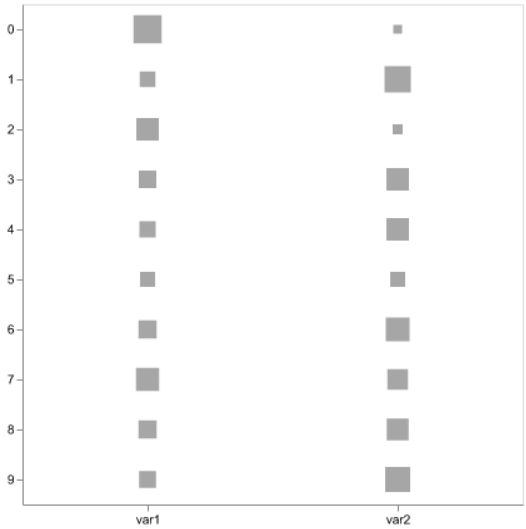


EncQA Question: Are the areas of the squares for var1 and var2 correlated?

Formatted Text Prompt: Answer using only a single word or letter from the options provided.
Are the areas of the squares for var1 and var2 correlated?
Options: yes, no

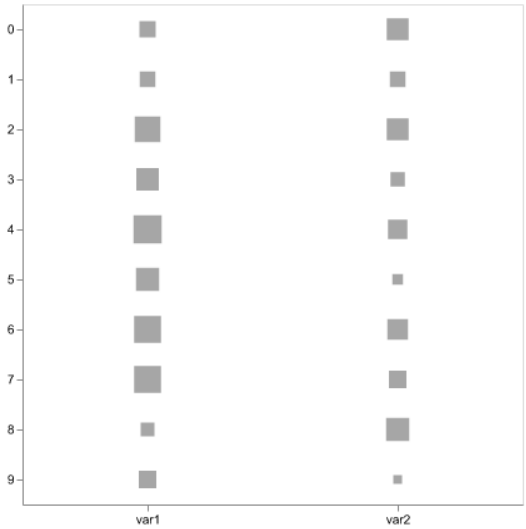


EncQA Question: Are the areas of the squares for var1 and var2 correlated?

Formatted Text Prompt: Answer using only a single word or letter from the options provided.
Are the areas of the squares for var1 and var2 correlated?
Options: yes, no

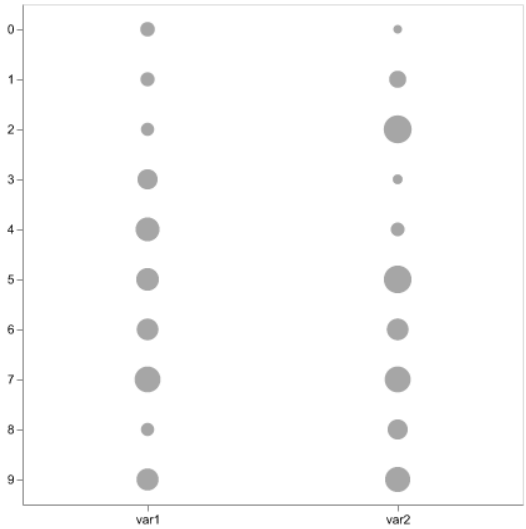


EncQA Question: Are the areas of the circles for var1 and var2 correlated?

Formatted Text Prompt: Answer using only a single word or letter from the options provided.
Are the areas of the circles for var1 and var2 correlated?
Options: no, yes

## Task:correlate_values Encoding:length

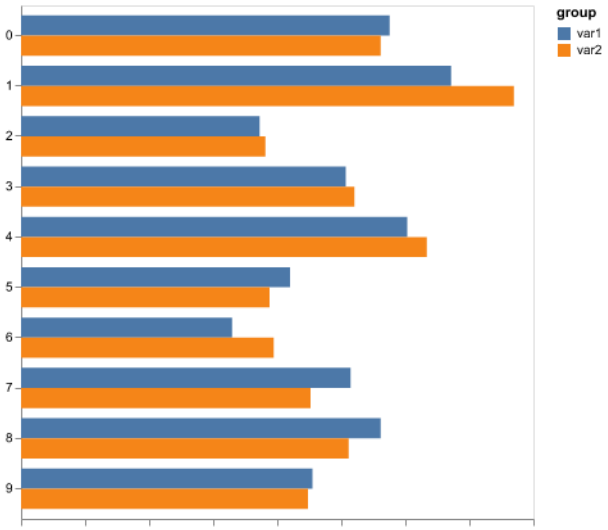


EncQA Question: Are the lengths of the bars for var1 and var2 correlated?

Formatted Text Prompt: Answer using only a single word or letter from the options provided.
Are the lengths of the bars for var1 and var2 correlated?
Options: yes, no

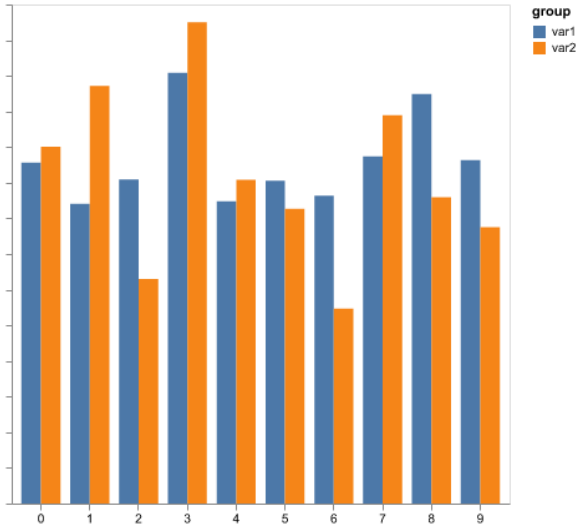


EncQA Question: Are the lengths of the bars for var1 and var2 correlated?

Formatted Text Prompt: Answer using only a single word or letter from the options provided.
Are the lengths of the bars for var1 and var2 correlated?
Options: no, yes

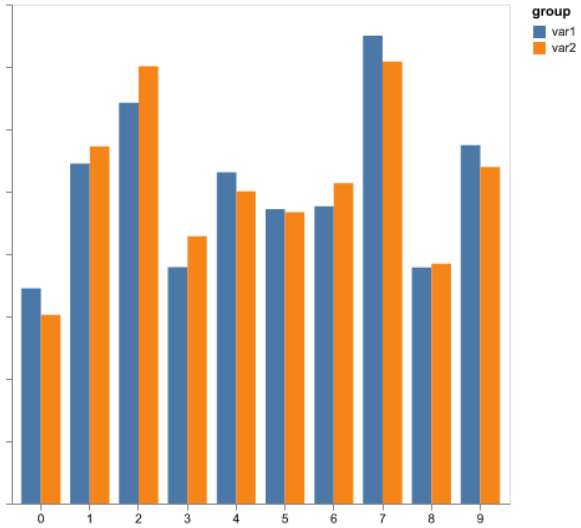


EncQA Question: Are the lengths of the bars for var1 and var2 correlated?

Formatted Text Prompt: Answer using only a single word or letter from the options provided.
Are the lengths of the bars for var1 and var2 correlated?
Options: no, yes

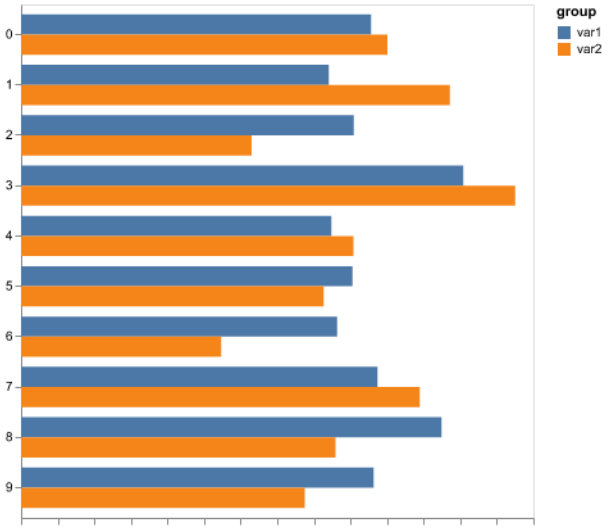


EncQA Question: Are the lengths of the bars for var1 and var2 correlated?

Formatted Text Prompt: Answer using only a single word or letter from the options provided.
Are the lengths of the bars for var1 and var2 correlated?
Options: no, yes

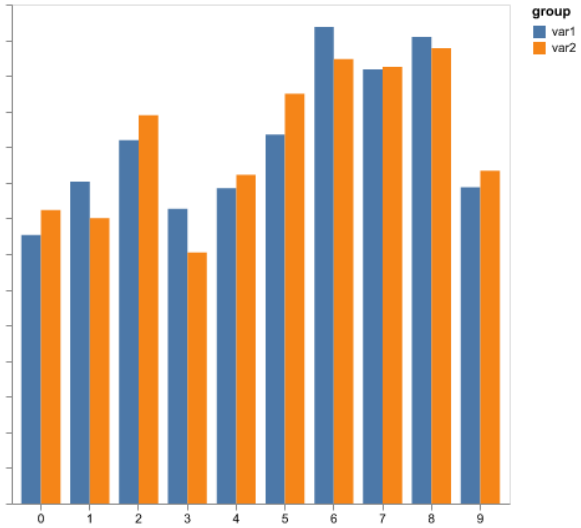


EncQA Question: Are the lengths of the bars for var1 and var2 correlated?

Formatted Text Prompt: Answer using only a single word or letter from the options provided.
Are the lengths of the bars for var1 and var2 correlated?
Options: yes, no

## Task:correlate_values_relative Encoding:color_quantitative

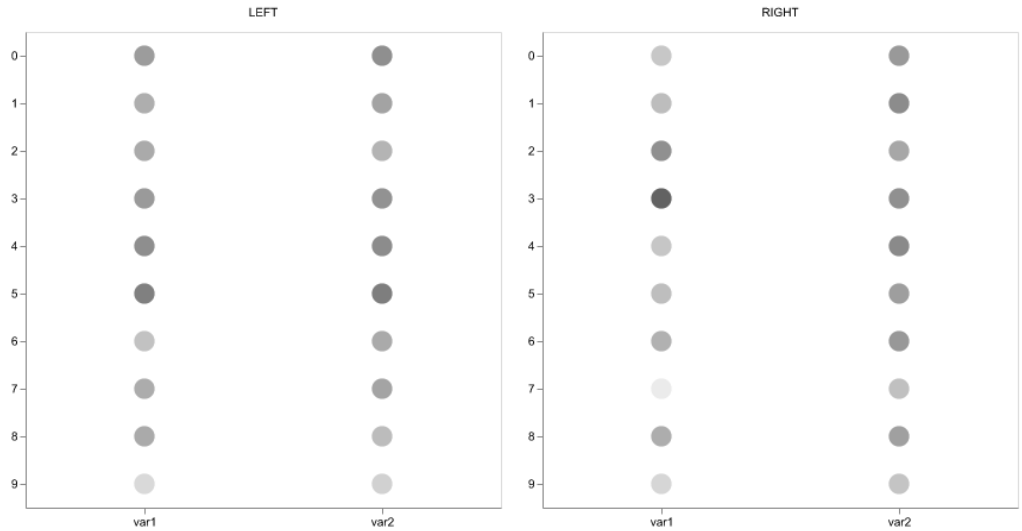


EncQA Question: In which chart are the lightness of the cirlces for var1 and var2 more correlated?

Formatted Text Prompt: Answer using only a single word or letter from the options provided.
In which chart are the lightness of the cirlces for var1 and var2 more correlated?
Options: RIGHT, LEFT

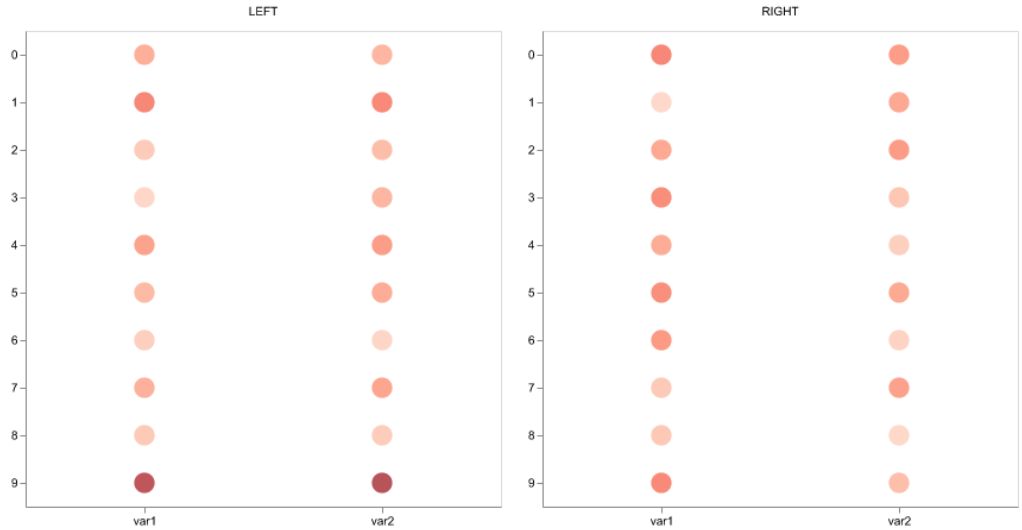


EncQA Question: In which chart are the lightness of the cirlces for var1 and var2 more correlated?

Formatted Text Prompt: Answer using only a single word or letter from the options provided.
In which chart are the lightness of the cirlces for var1 and var2 more correlated?
Options: RIGHT, LEFT

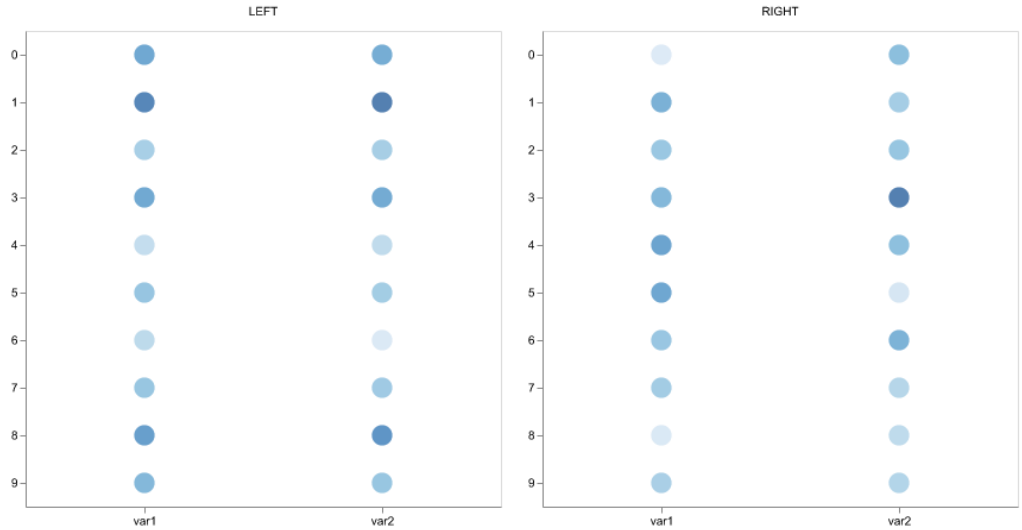


EncQA Question: In which chart are the lightness of the cirlces for var1 and var2 more correlated?

Formatted Text Prompt: Answer using only a single word or letter from the options provided.
In which chart are the lightness of the cirlces for var1 and var2 more correlated?
Options: LEFT, RIGHT

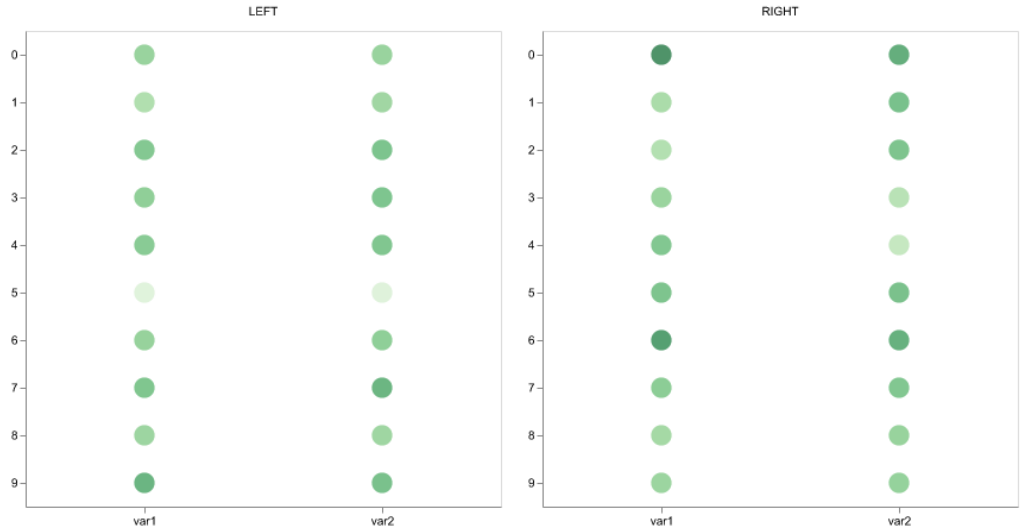

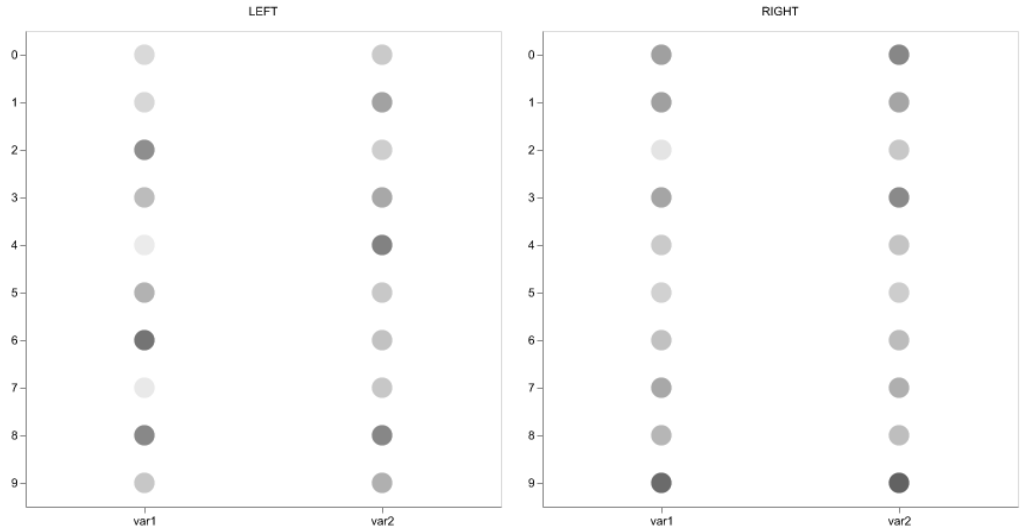

EncQA Question: In which chart are the lightness of the cirlces for var1 and var2 more correlated?

Formatted Text Prompt: Answer using only a single word or letter from the options provided.
In which chart are the lightness of the cirlces for var1 and var2 more correlated?
Options: LEFT, RIGHT

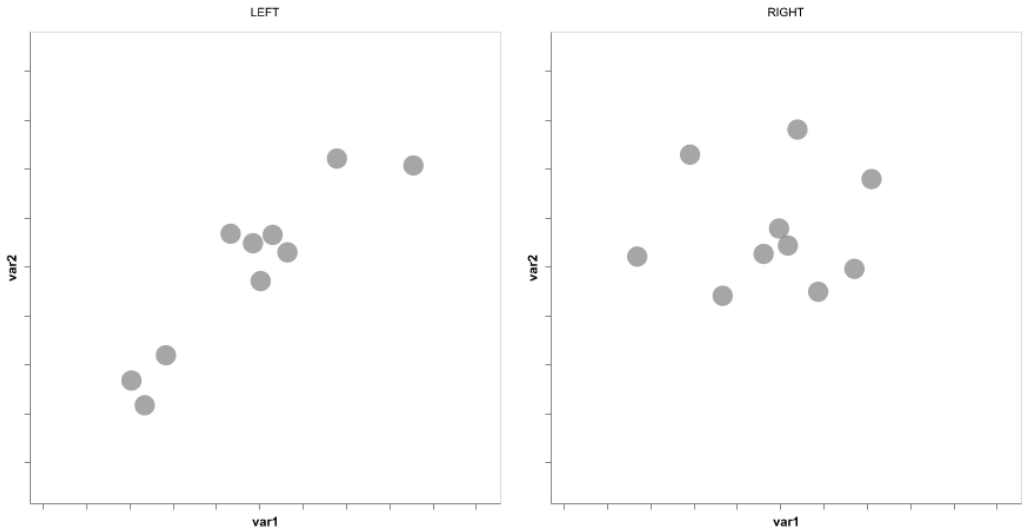

EncQA Question: In which chart are the lightness of the cirlces for var1 and var2 more correlated?

Formatted Text Prompt: Answer using only a single word or letter from the options provided.
In which chart are the lightness of the cirlces for var1 and var2 more correlated?
Options: RIGHT, LEFT

## Task:correlate_values_relative Encoding:position

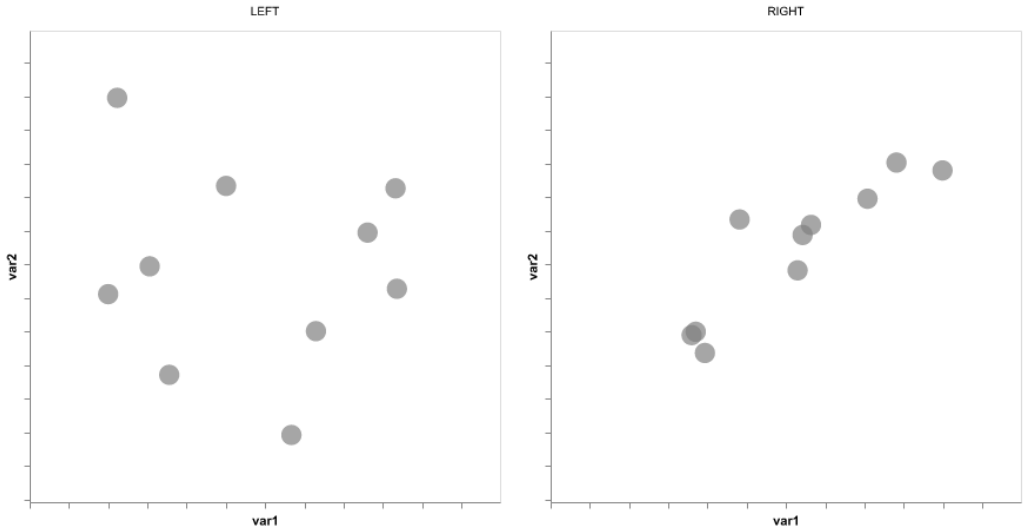

EncQA Question: In which chart are var1 and var2 more correlated?

Formatted Text Prompt: Answer using only a single word or letter from the options provided.
In which chart are var1 and var2 more correlated?
Options: RIGHT, LEFT

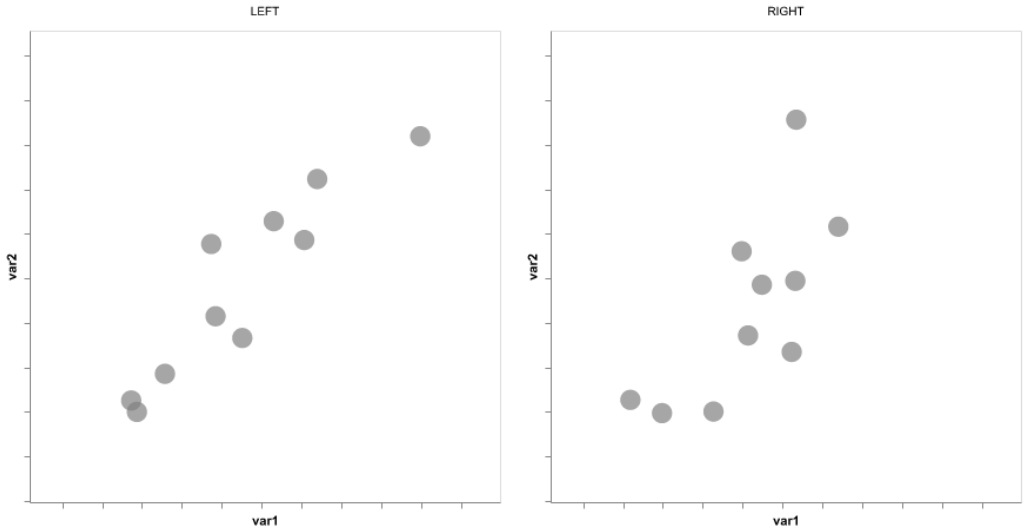

EncQA Question: In which chart are var1 and var2 more correlated?

Formatted Text Prompt: Answer using only a single word or letter from the options provided.
In which chart are var1 and var2 more correlated?
Options: LEFT, RIGHT

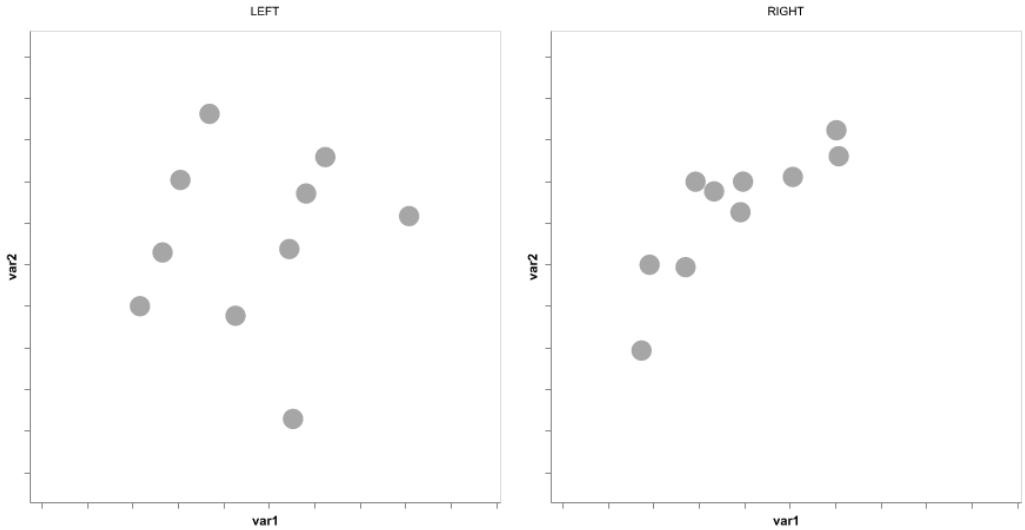

EncQA Question: In which chart are var1 and var2 more correlated?

Formatted Text Prompt: Answer using only a single word or letter from the options provided.
In which chart are var1 and var2 more correlated?
Options: LEFT, RIGHT

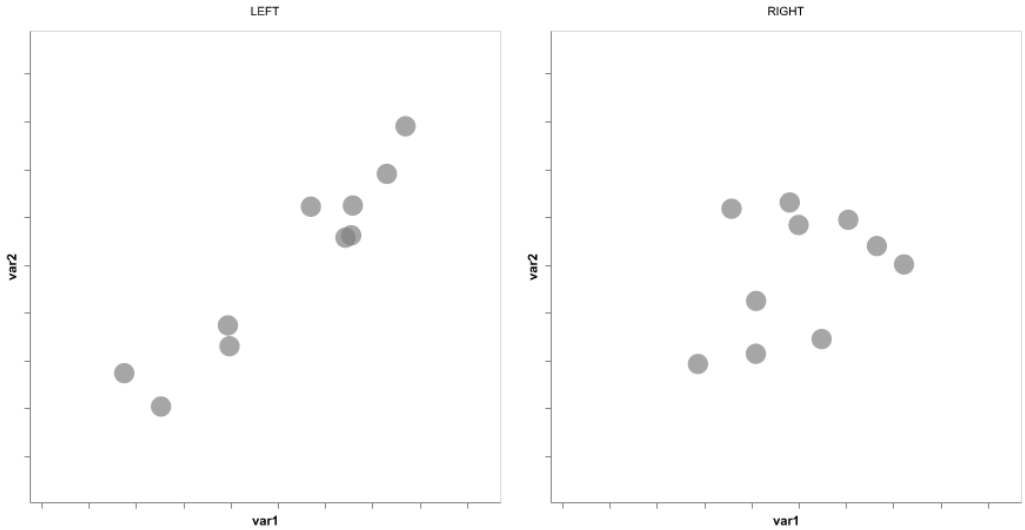

EncQA Question: In which chart are var1 and var2 more correlated?

Formatted Text Prompt: Answer using only a single word or letter from the options provided.
In which chart are var1 and var2 more correlated?
Options: RIGHT, LEFT

EncQA Question: In which chart are var1 and var2 more correlated?

Formatted Text Prompt: Answer using only a single word or letter from the options provided.
In which chart are var1 and var2 more correlated?
Options: RIGHT, LEFT

## Task:correlate_values_relative Encoding:area

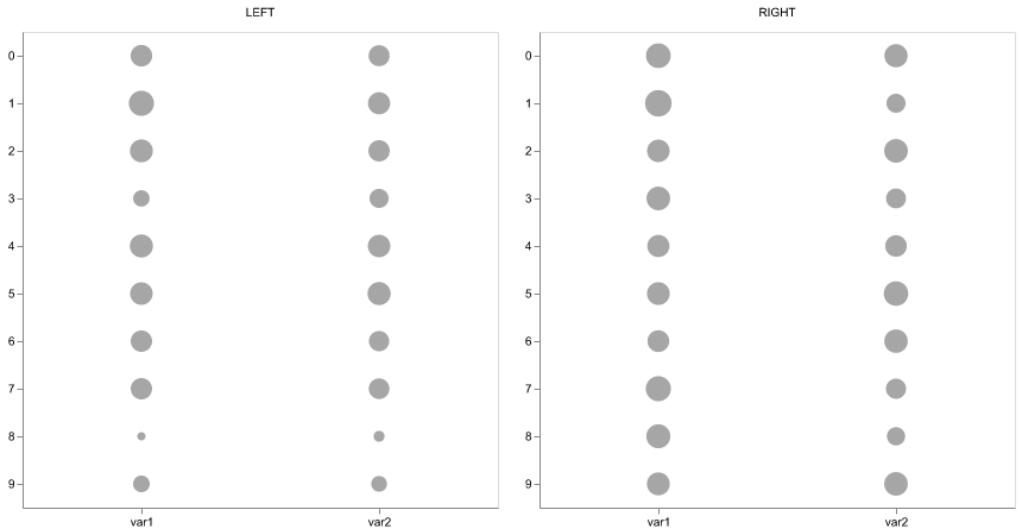


EncQA Question: In which chart are the areas of the circles for var1 and var2 more correlated?

Formatted Text Prompt: Answer using only a single word or letter from the options provided.
In which chart are the areas of the circles for var1 and var2 more correlated?
Options: RIGHT, LEFT

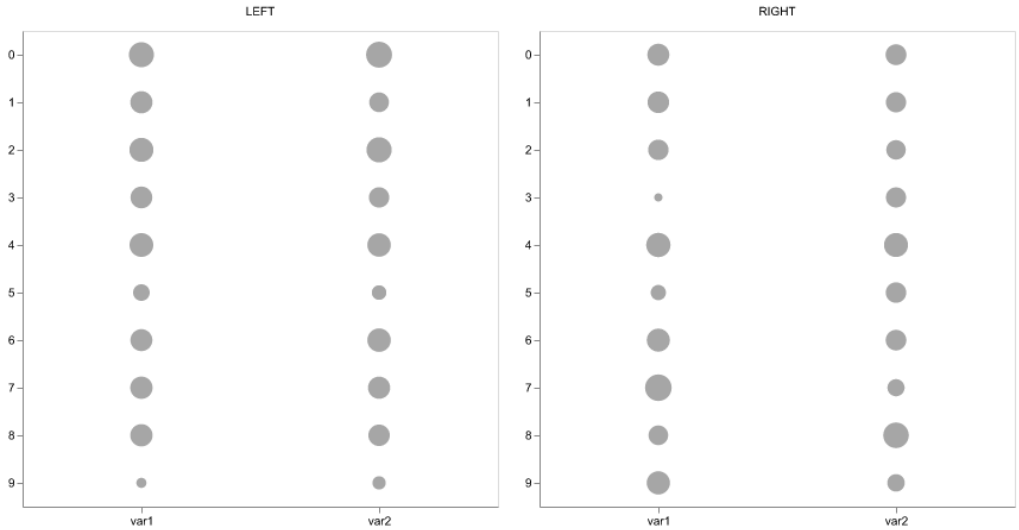


EncQA Question: In which chart are the areas of the circles for var1 and var2 more correlated?

Formatted Text Prompt: Answer using only a single word or letter from the options provided.
In which chart are the areas of the circles for var1 and var2 more correlated?
Options: RIGHT, LEFT

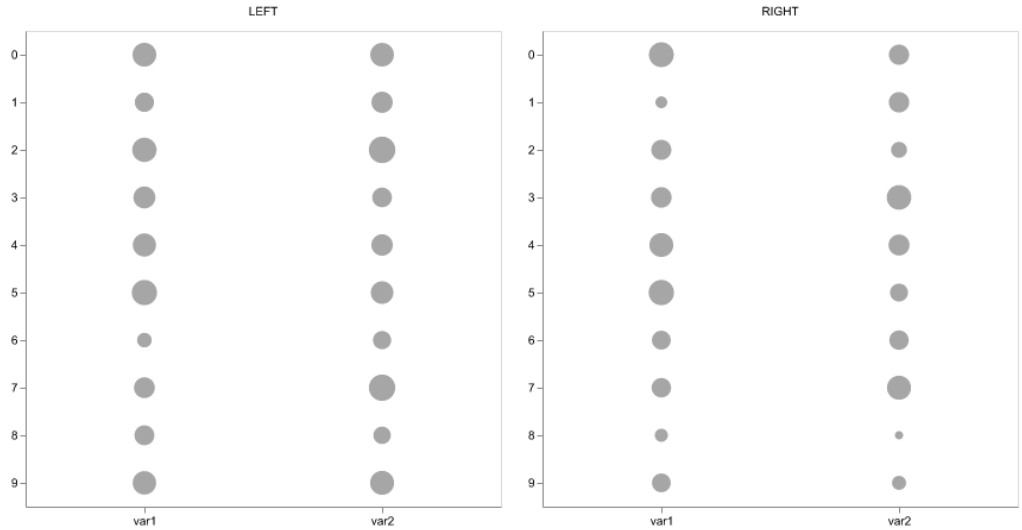


EncQA Question: In which chart are the areas of the circles for var1 and var2 more correlated?

Formatted Text Prompt: Answer using only a single word or letter from the options provided.
In which chart are the areas of the circles for var1 and var2 more correlated?
Options: RIGHT, LEFT

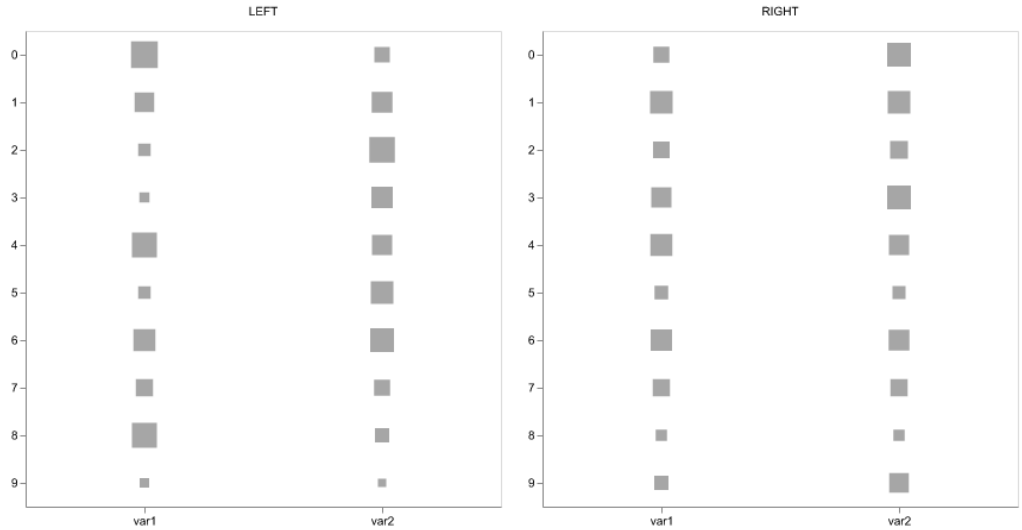


EncQA Question: In which chart are the areas of the squares for var1 and var2 more correlated?

Formatted Text Prompt: Answer using only a single word or letter from the options provided.
In which chart are the areas of the squares for var1 and var2 more correlated?
Options: RIGHT, LEFT

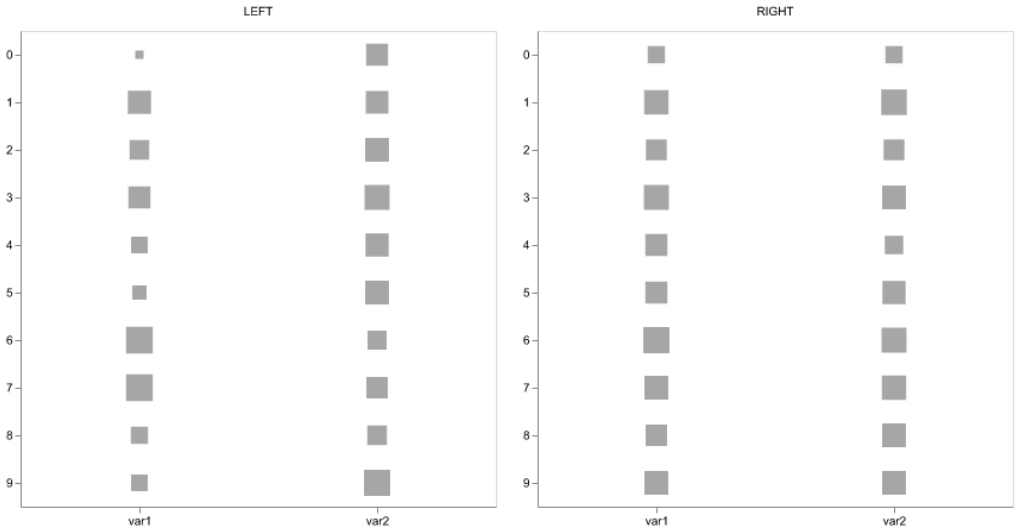


EncQA Question: In which chart are the areas of the squares for var1 and var2 more correlated?

Formatted Text Prompt: Answer using only a single word or letter from the options provided.
In which chart are the areas of the squares for var1 and var2 more correlated?
Options: RIGHT, LEFT

## Task:correlate_values_relative Encoding:length

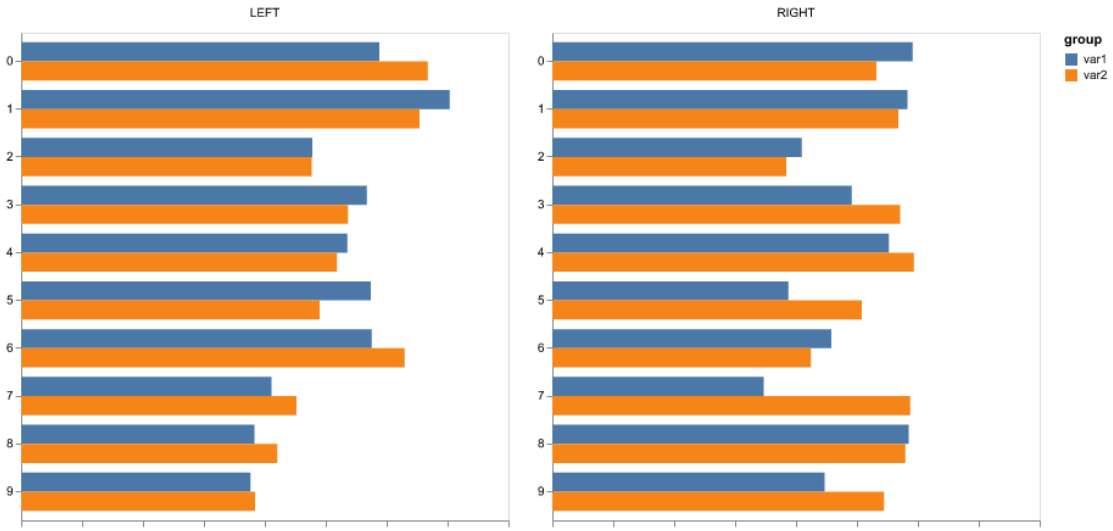


EncQA Question: In which chart are the lengths of the bars for var1 and var2 more correlated?

Formatted Text Prompt: Answer using only a single word or letter from the options provided.
In which chart are the lengths of the bars for var1 and var2 more correlated?
Options: RIGHT, LEFT

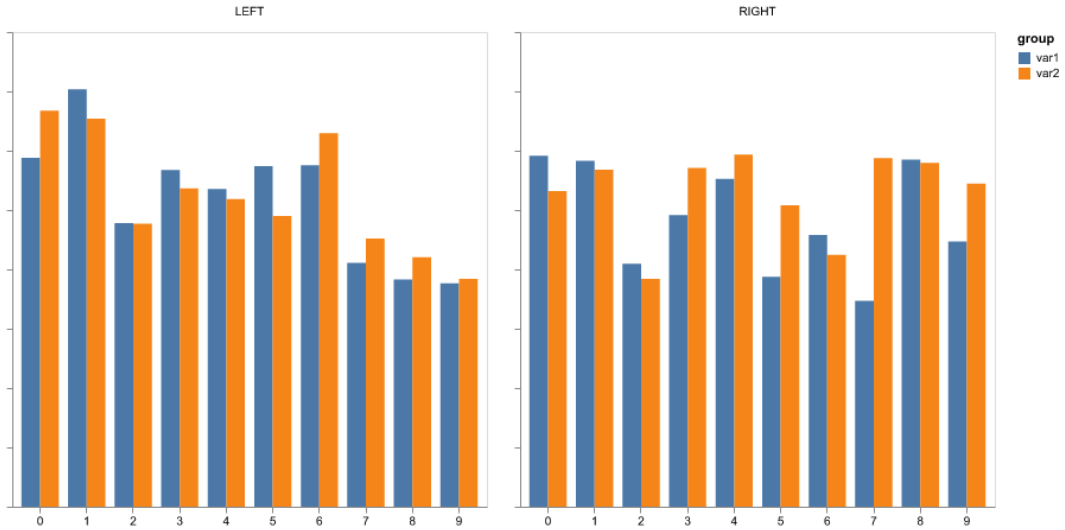


EncQA Question: In which chart are the lengths of the bars for var1 and var2 more correlated?

Formatted Text Prompt: Answer using only a single word or letter from the options provided.
In which chart are the lengths of the bars for var1 and var2 more correlated?
Options: LEFT, RIGHT

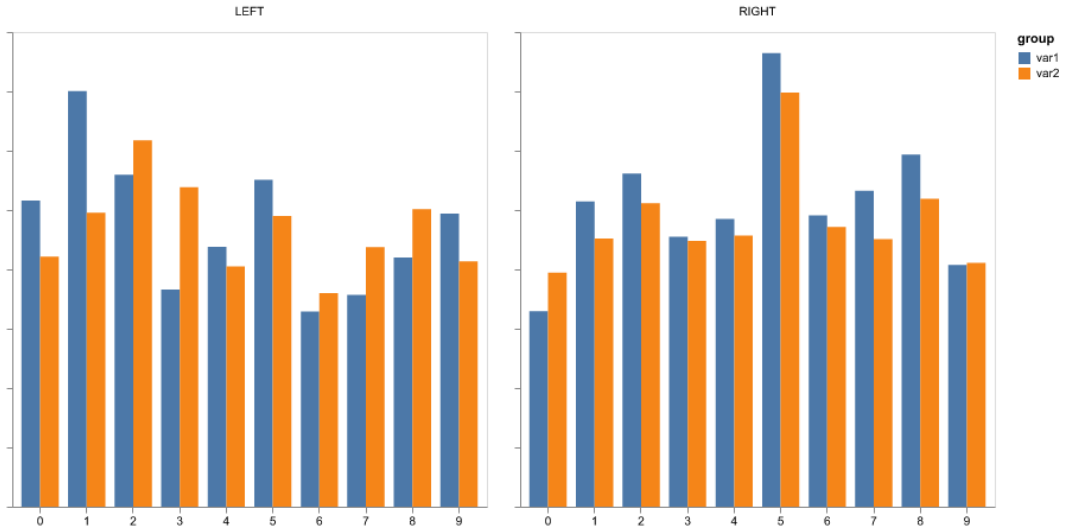


EncQA Question: In which chart are the lengths of the bars for var1 and var2 more correlated?

Formatted Text Prompt: Answer using only a single word or letter from the options provided.
In which chart are the lengths of the bars for var1 and var2 more correlated?
Options: LEFT, RIGHT

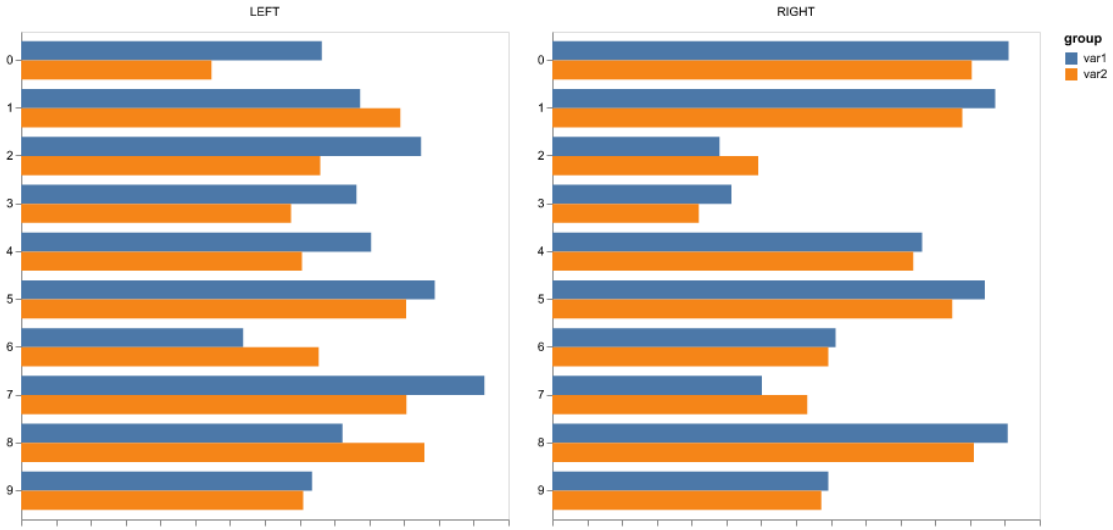


EncQA Question: In which chart are the lengths of the bars for var1 and var2 more correlated?

Formatted Text Prompt: Answer using only a single word or letter from the options provided.
In which chart are the lengths of the bars for var1 and var2 more correlated?
Options: RIGHT, LEFT

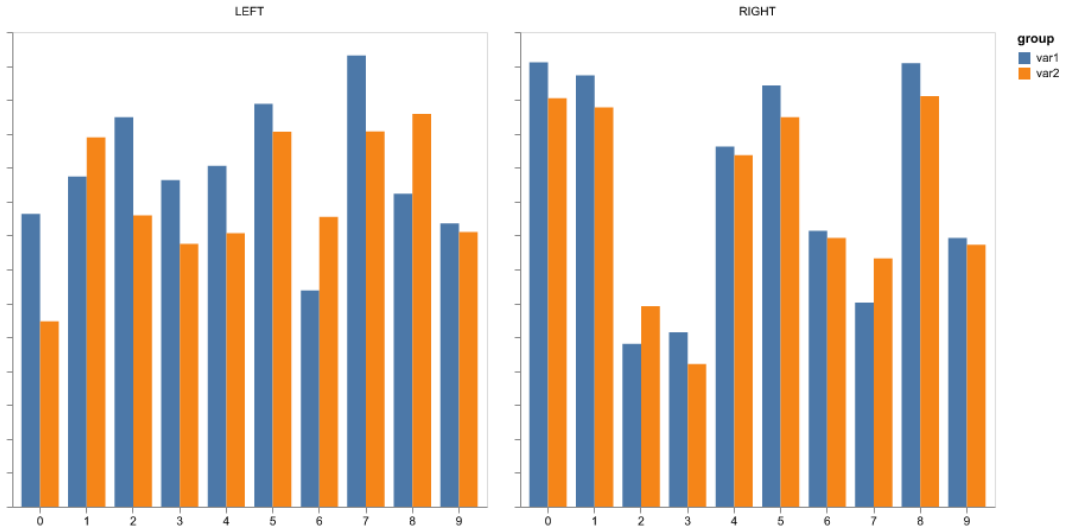


EncQA Question: In which chart are the lengths of the bars for var1 and var2 more correlated?

Formatted Text Prompt: Answer using only a single word or letter from the options provided.
In which chart are the lengths of the bars for var1 and var2 more correlated?
Options: RIGHT, LEFT

**Task:compute_derived_value_exact Encoding:color_nominal**

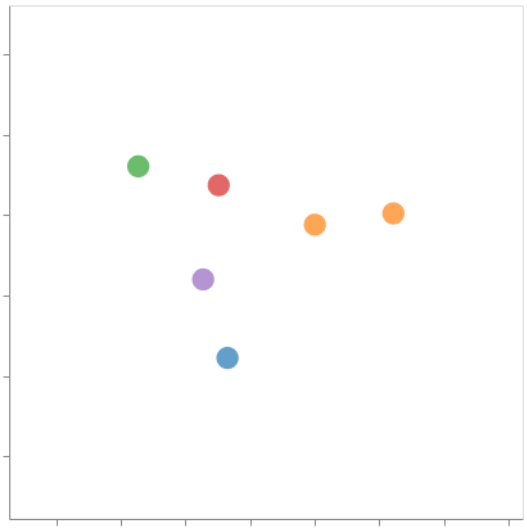

EncQA Question: What is the average number of observations per color?

Formatted Text Prompt: Answer using only a single number.
What is the average number of observations per color?

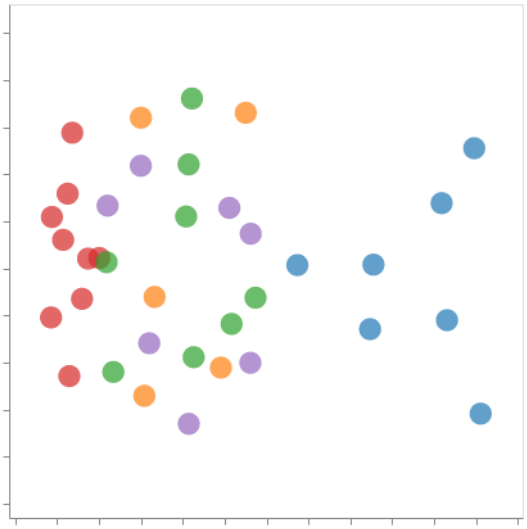

EncQA Question: What is the average number of observations per color?

Formatted Text Prompt: Answer using only a single number.
What is the average number of observations per color?

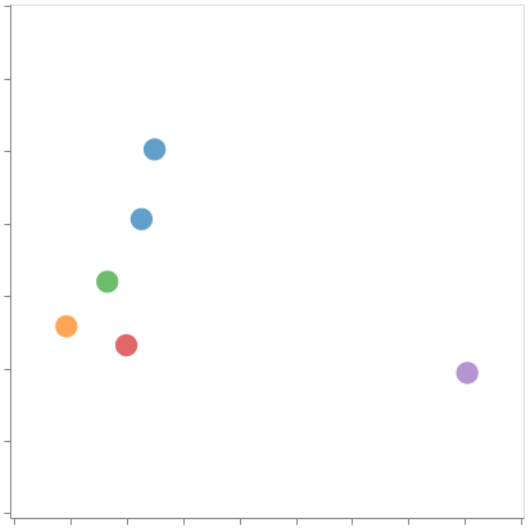

EncQA Question: What is the average number of observations per color?

Formatted Text Prompt: Answer using only a single number.
What is the average number of observations per color?

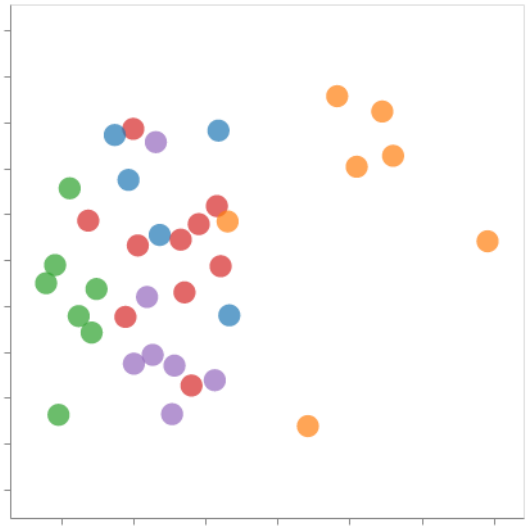

EncQA Question: What is the average number of observations per color?

Formatted Text Prompt: Answer using only a single number.
What is the average number of observations per color?

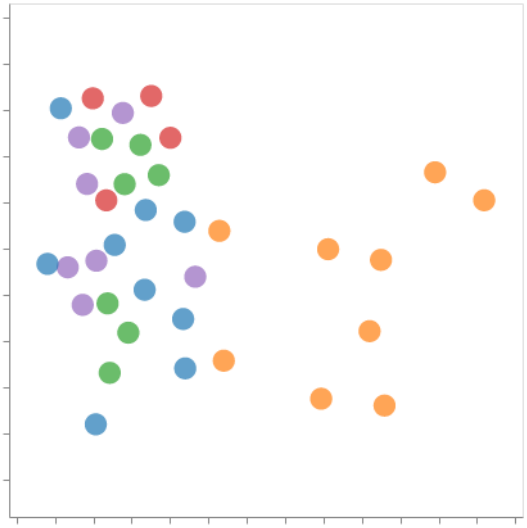

EncQA Question: What is the average number of observations per color?

Formatted Text Prompt: Answer using only a single number.
What is the average number of observations per color?

## Task:compute_derived_value_exact Encoding:color_quantitative

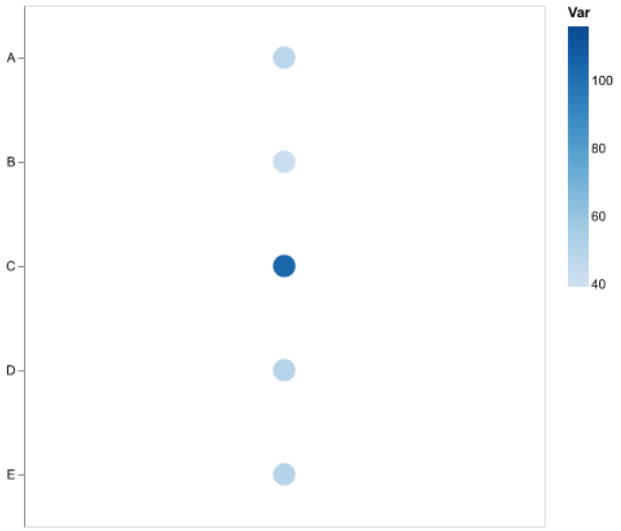

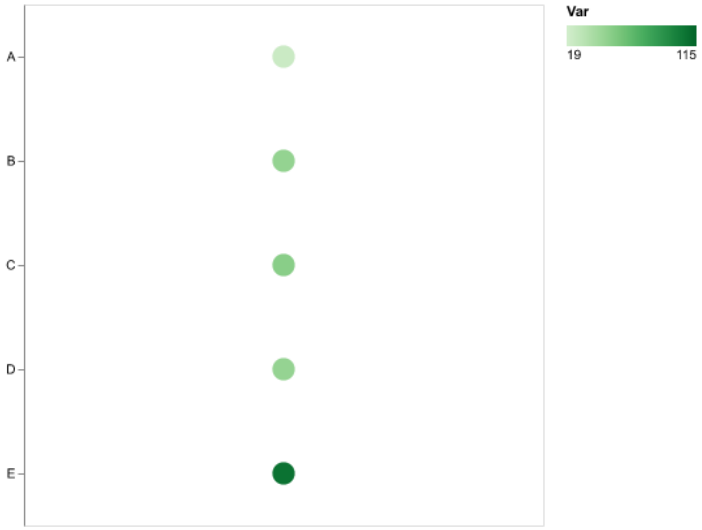

EncQA Question: What is the average value of Var?

Formatted Text Prompt: Answer using only a single number.
What is the average value of Var?

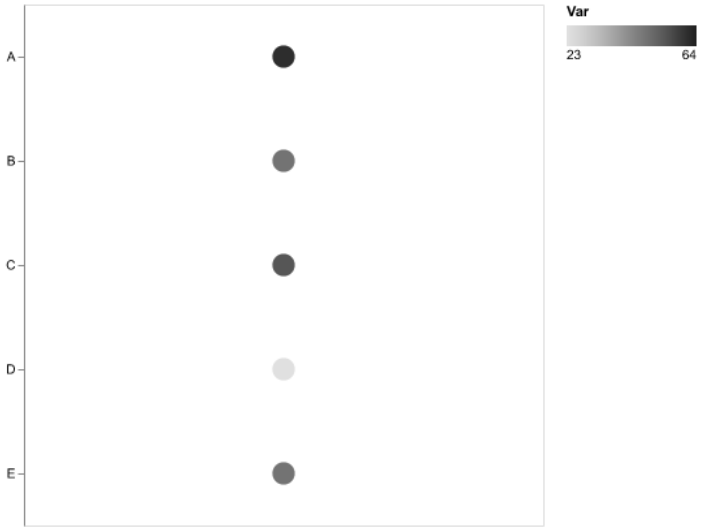

EncQA Question: What is the average value of Var?

Formatted Text Prompt: Answer using only a single number.
What is the average value of Var?

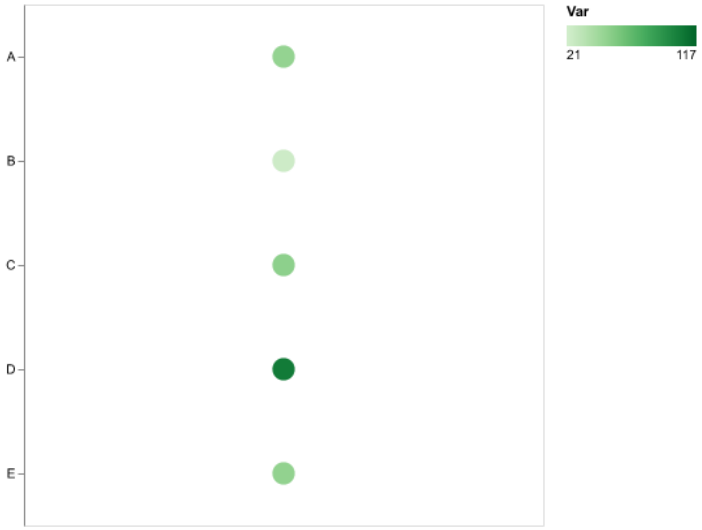

EncQA Question: What is the average value of Var?

Formatted Text Prompt: Answer using only a single number.
What is the average value of Var?

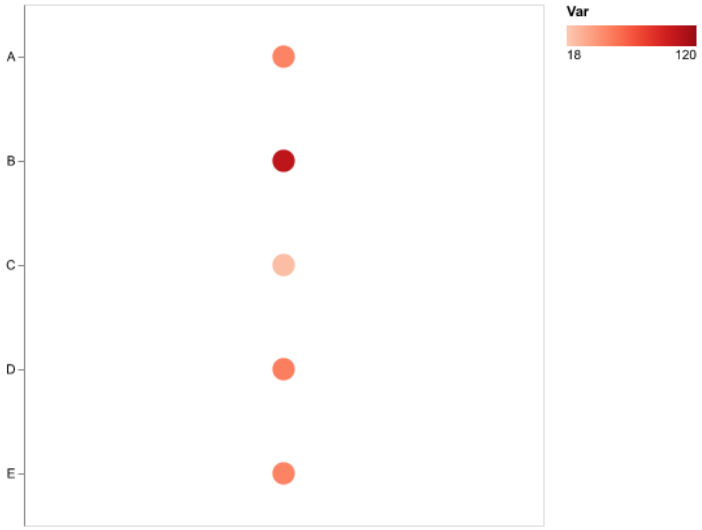

EncQA Question: What is the average value of Var?

Formatted Text Prompt: Answer using only a single number.
What is the average value of Var?

EncQA Question: What is the average value of Var?

Formatted Text Prompt: Answer using only a single number.
What is the average value of Var?

## Task:compute_derived_value_exact Encoding:position

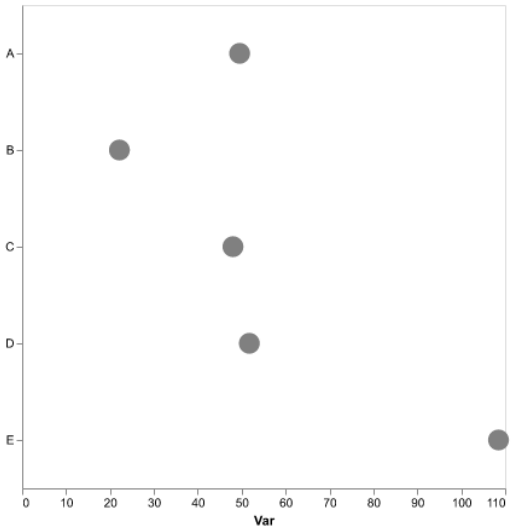

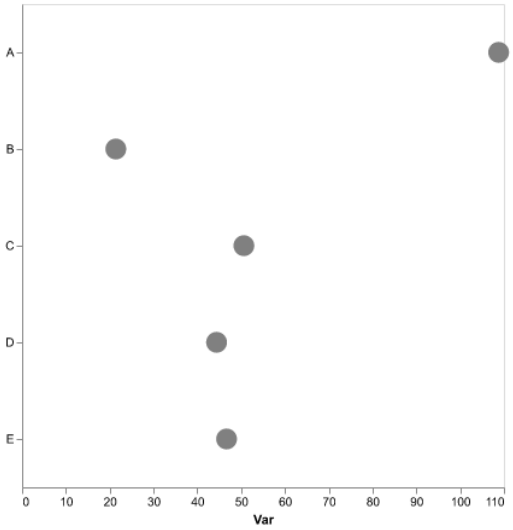

EncQA Question: What is the average value of Var?

Formatted Text Prompt: Answer using only a single number.
What is the average value of Var?

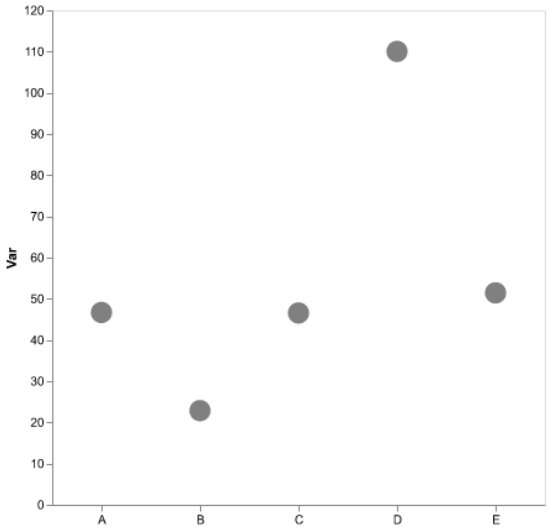

EncQA Question: What is the average value of Var?

Formatted Text Prompt: Answer using only a single number.
What is the average value of Var?

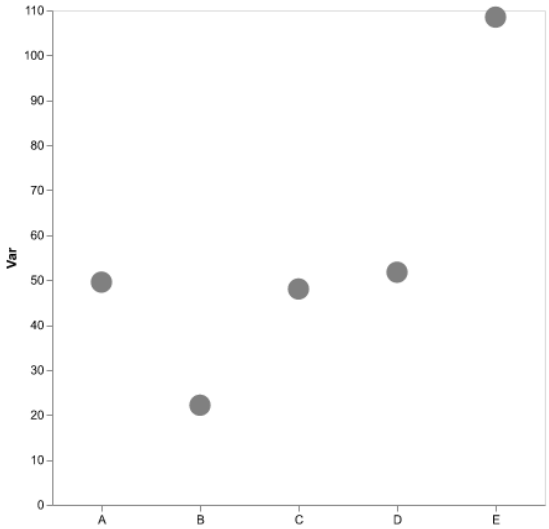

EncQA Question: What is the average value of Var?

Formatted Text Prompt: Answer using only a single number.
What is the average value of Var?

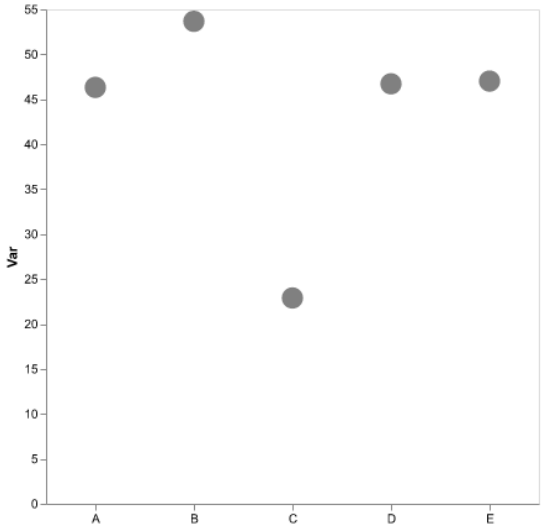

EncQA Question: What is the average value of Var?

Formatted Text Prompt: Answer using only a single number.
What is the average value of Var?

EncQA Question: What is the average value of Var?

Formatted Text Prompt: Answer using only a single number.
What is the average value of Var?

## Task:compute_derived_value_exact Encoding:area

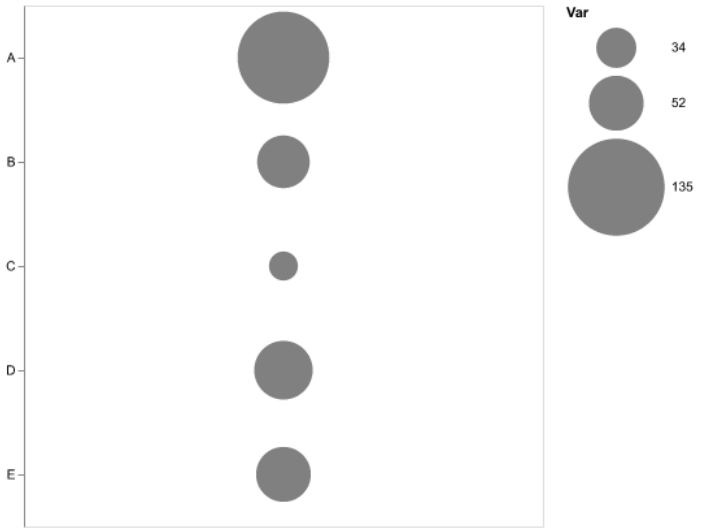

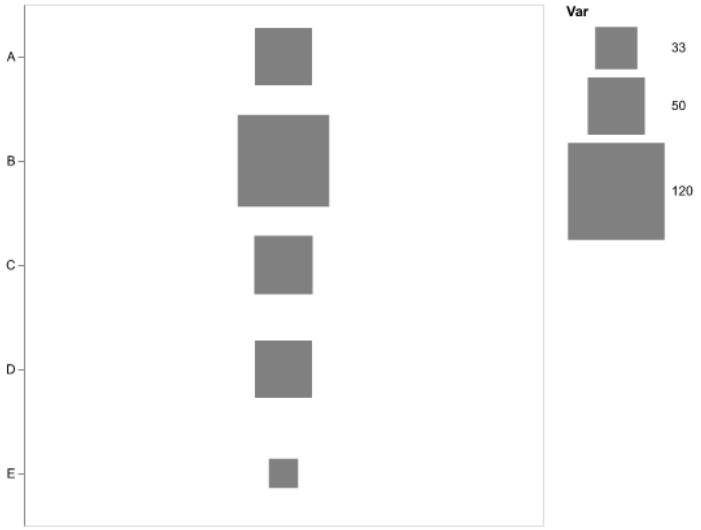

EncQA Question: What is the average value of Var?

Formatted Text Prompt: Answer using only a single number.
What is the average value of Var?

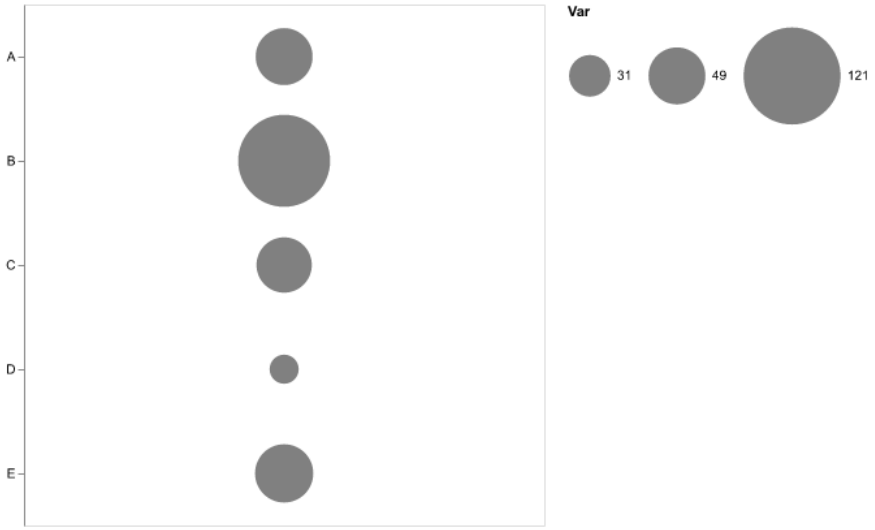

EncQA Question: What is the average value of Var?

Formatted Text Prompt: Answer using only a single number.
What is the average value of Var?

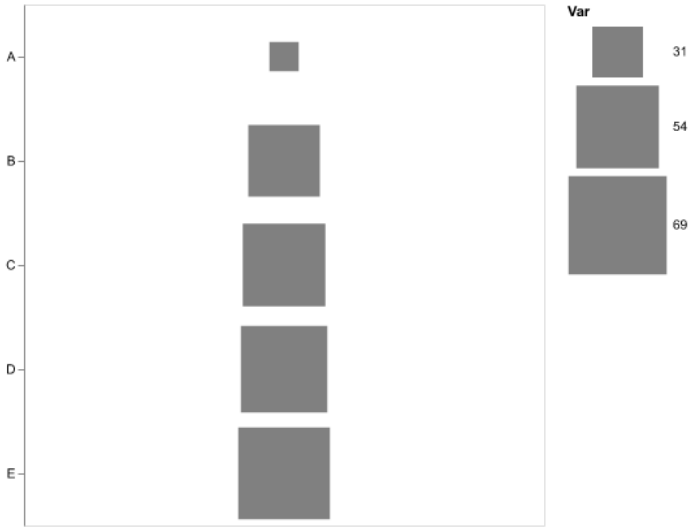

EncQA Question: What is the average value of Var?

Formatted Text Prompt: Answer using only a single number.
What is the average value of Var?

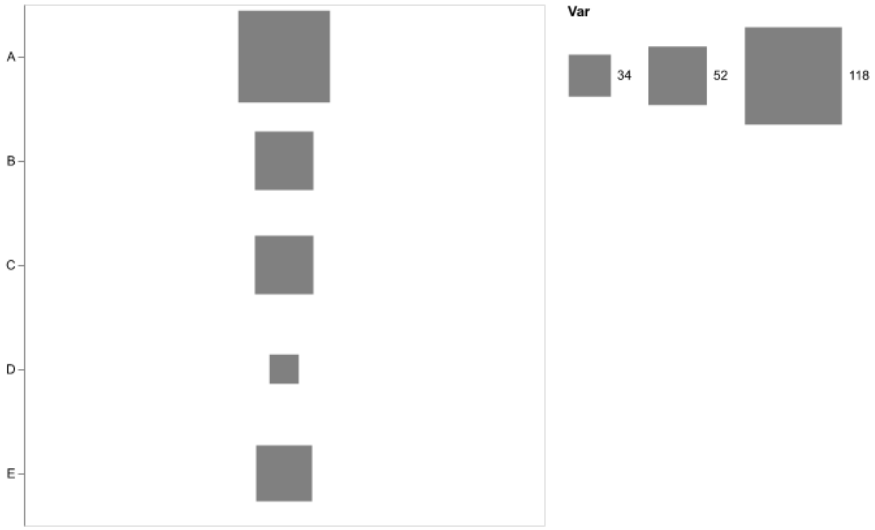

EncQA Question: What is the average value of Var?

Formatted Text Prompt: Answer using only a single number.
What is the average value of Var?

EncQA Question: What is the average value of Var?

Formatted Text Prompt: Answer using only a single number.
What is the average value of Var?

## Task:compute_derived_value_exact Encoding:shape

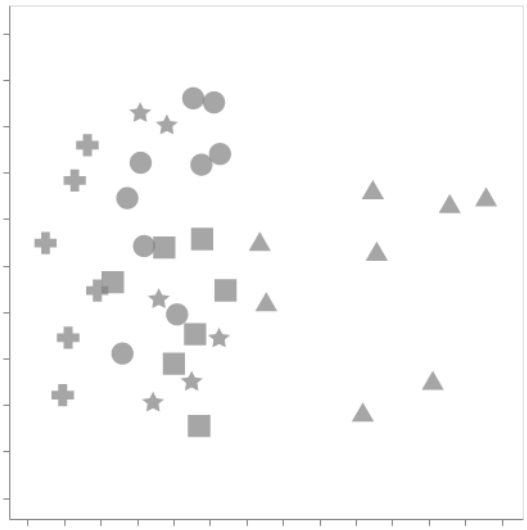

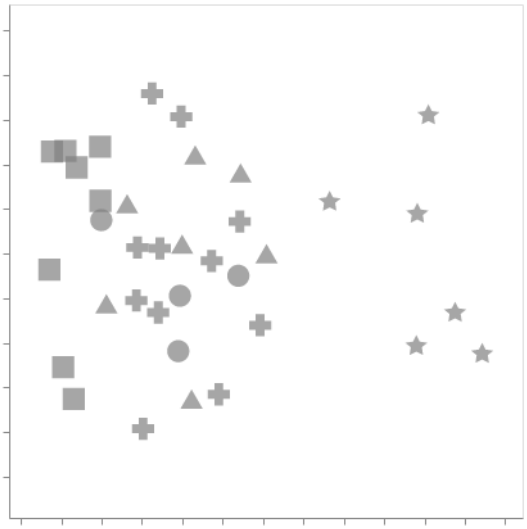

EncQA Question: What is the average number of observations per shape?

Formatted Text Prompt: Answer using only a single number.
What is the average number of observations per shape?

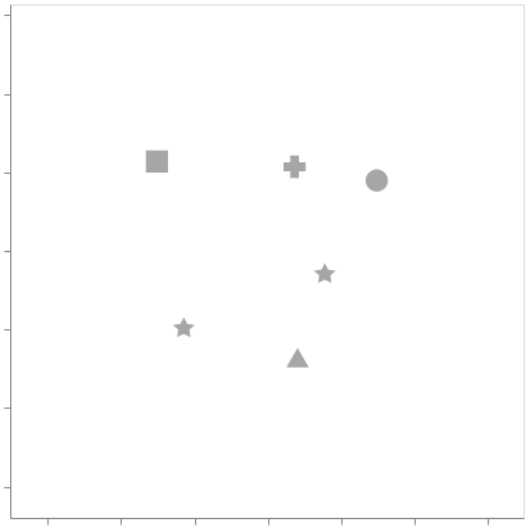

EncQA Question: What is the average number of observations per shape?

Formatted Text Prompt: Answer using only a single number.
What is the average number of observations per shape?

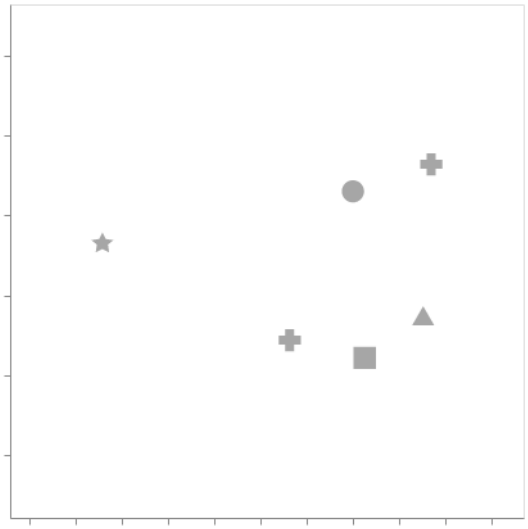

EncQA Question: What is the average number of observations per shape?

Formatted Text Prompt: Answer using only a single number.
What is the average number of observations per shape?

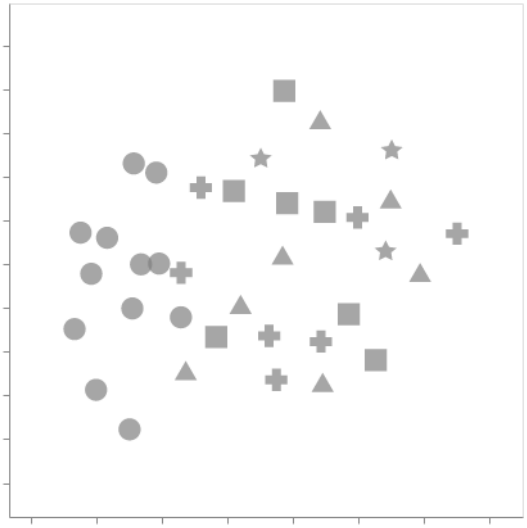

EncQA Question: What is the average number of observations per shape?

Formatted Text Prompt: Answer using only a single number.
What is the average number of observations per shape?

EncQA Question: What is the average number of observations per shape?

Formatted Text Prompt: Answer using only a single number.
What is the average number of observations per shape?

## Task:compute_derived_value_exact Encoding:length

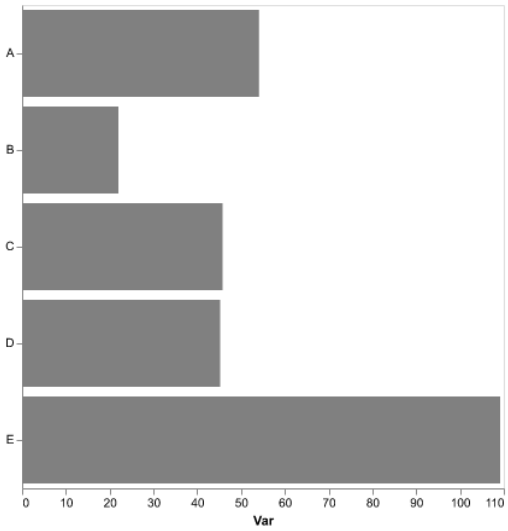

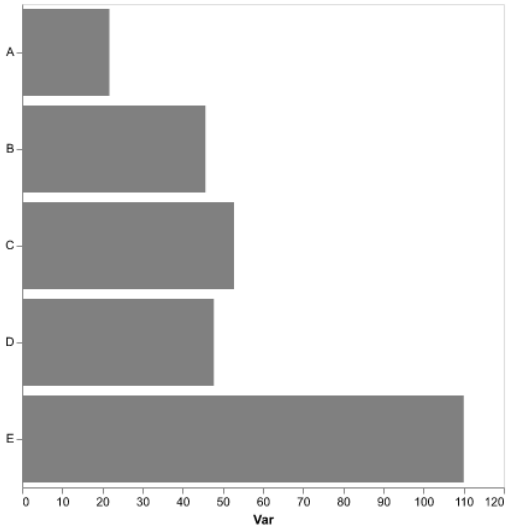

EncQA Question: What is the average value of Var?

Formatted Text Prompt: Answer using only a single number.
What is the average value of Var?

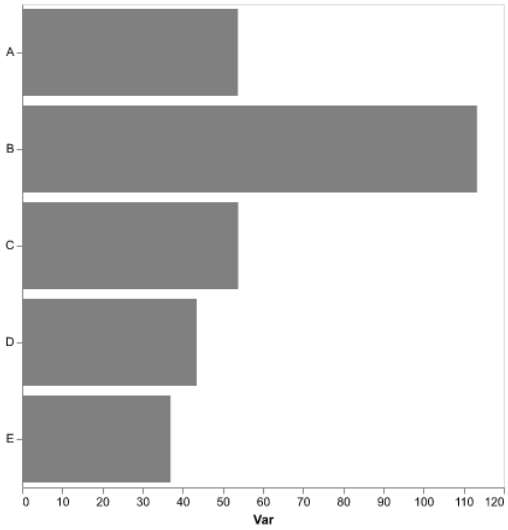

EncQA Question: What is the average value of Var?

Formatted Text Prompt: Answer using only a single number.
What is the average value of Var?

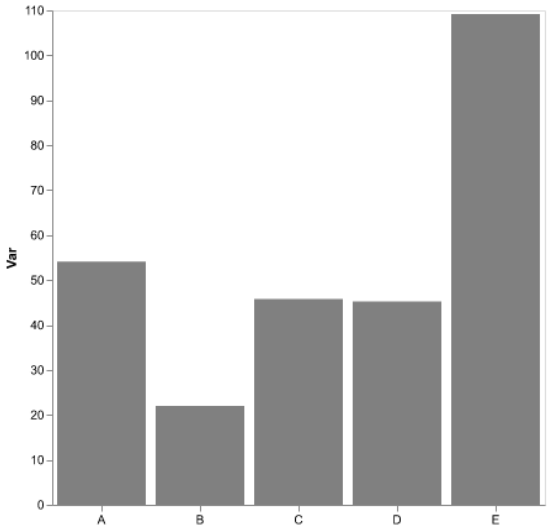

EncQA Question: What is the average value of Var?

Formatted Text Prompt: Answer using only a single number.
What is the average value of Var?

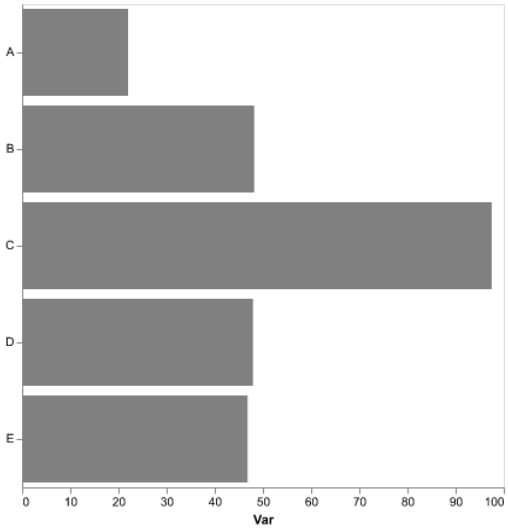

EncQA Question: What is the average value of Var?

Formatted Text Prompt: Answer using only a single number.
What is the average value of Var?

EncQA Question: What is the average value of Var?

Formatted Text Prompt: Answer using only a single number.
What is the average value of Var?

## Task:compute_derived_value_relative Encoding:color_nominal

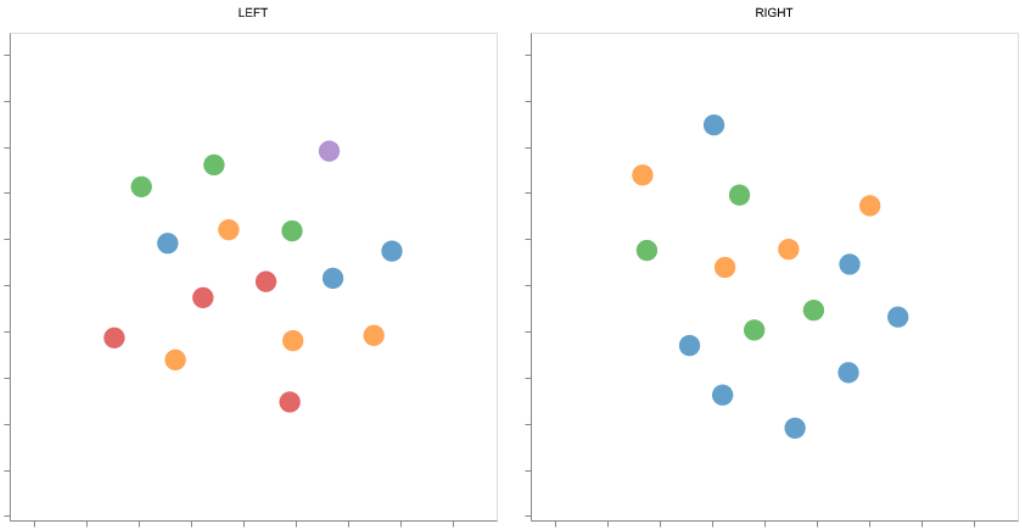

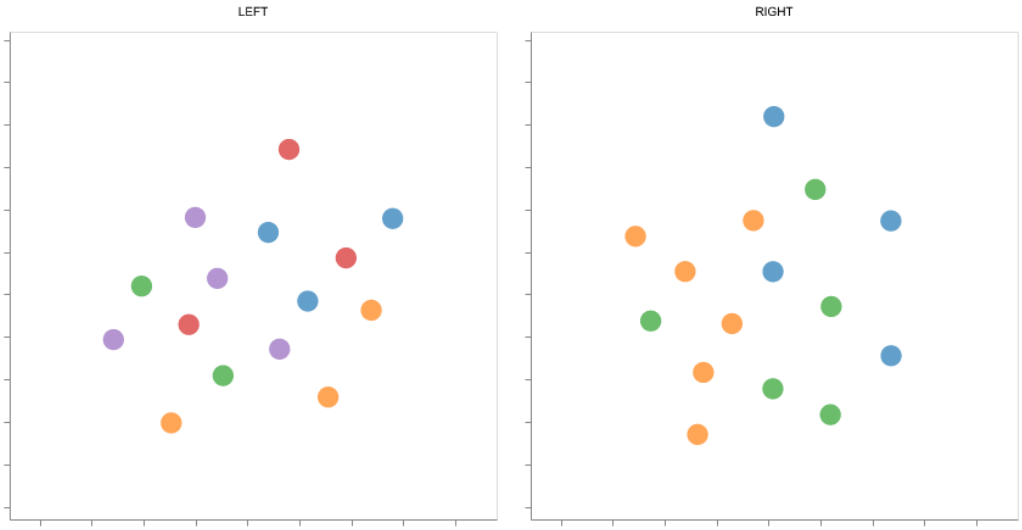

EncQA Question: Which chart has a higher average number of observations per colors

Formatted Text Prompt: Answer using only a single word or letter from the options provided.
Which chart has a higher average number of observations per colors
Options: LEFT, RIGHT

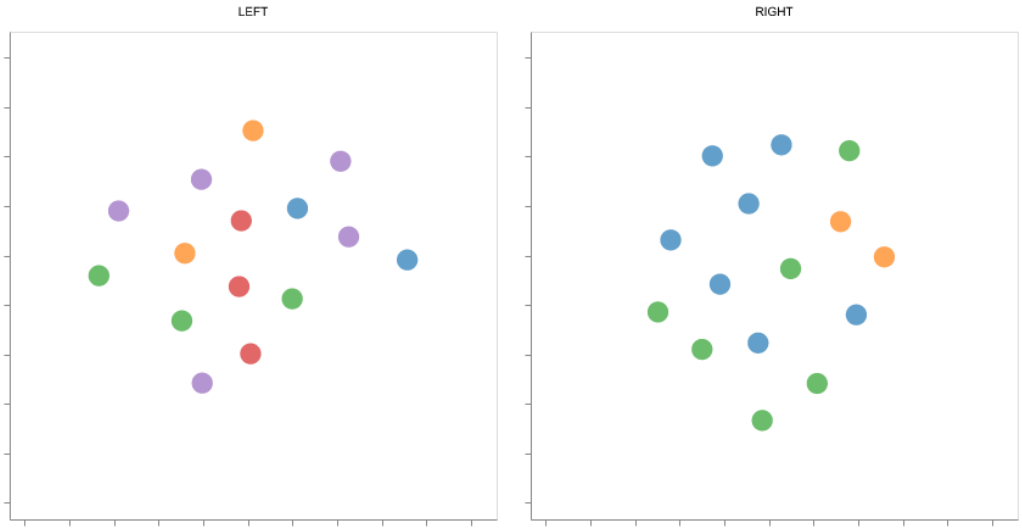

EncQA Question: Which chart has a higher average number of observations per colors

Formatted Text Prompt: Answer using only a single word or letter from the options provided.
Which chart has a higher average number of observations per colors
Options: RIGHT, LEFT

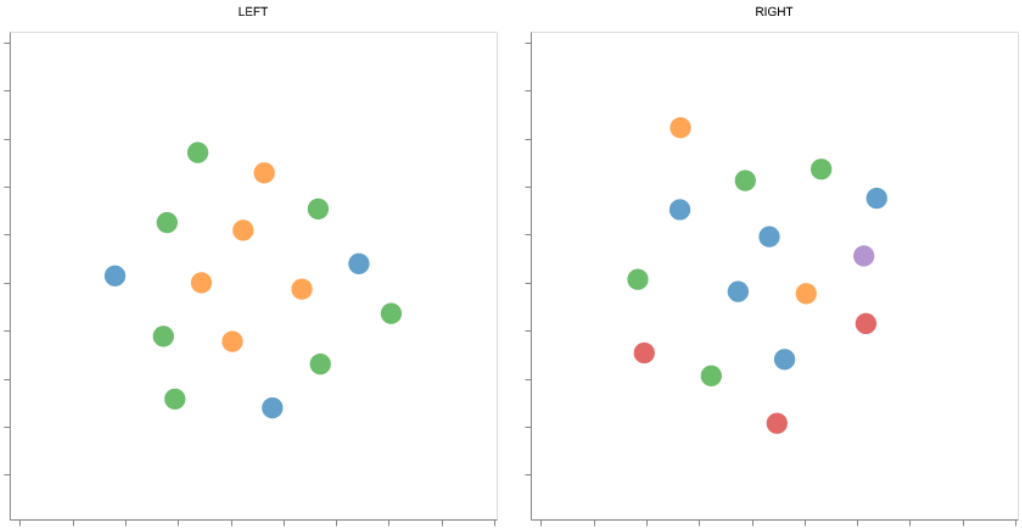

EncQA Question: Which chart has a higher average number of observations per colors

Formatted Text Prompt: Answer using only a single word or letter from the options provided.
Which chart has a higher average number of observations per colors
Options: LEFT, RIGHT

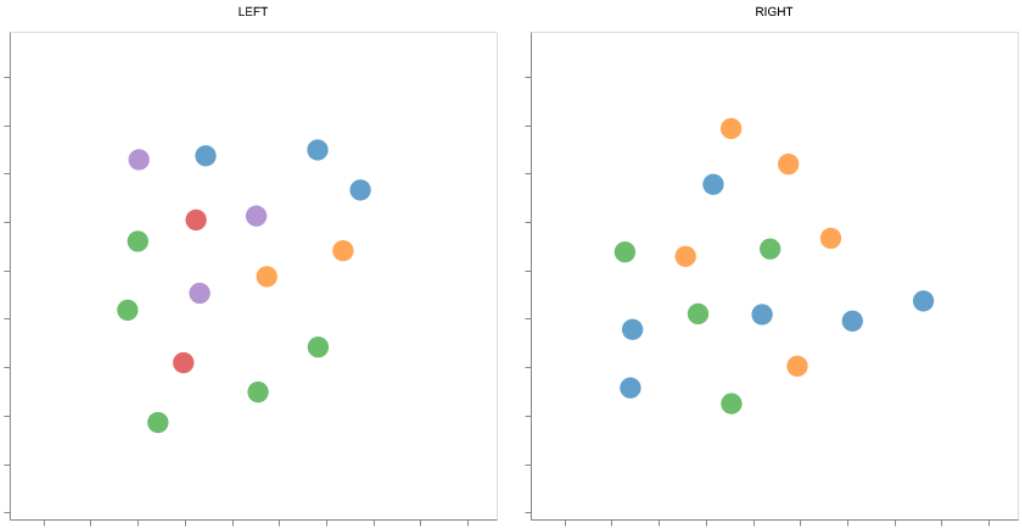

EncQA Question: Which chart has a higher average number of observations per colors

Formatted Text Prompt: Answer using only a single word or letter from the options provided.
Which chart has a higher average number of observations per colors
Options: RIGHT, LEFT

EncQA Question: Which chart has a higher average number of observations per colors

Formatted Text Prompt: Answer using only a single word or letter from the options provided.
Which chart has a higher average number of observations per colors
Options: LEFT, RIGHT

## Task:compute_derived_value_relative Encoding:color_quantitative

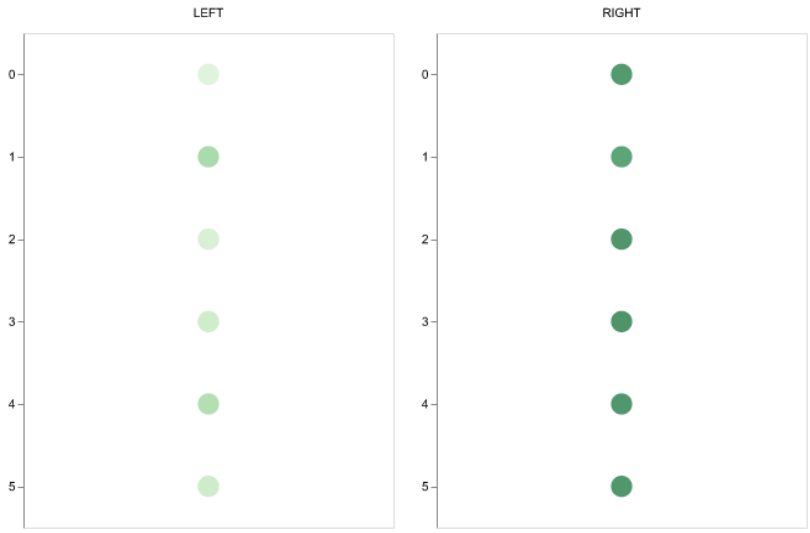

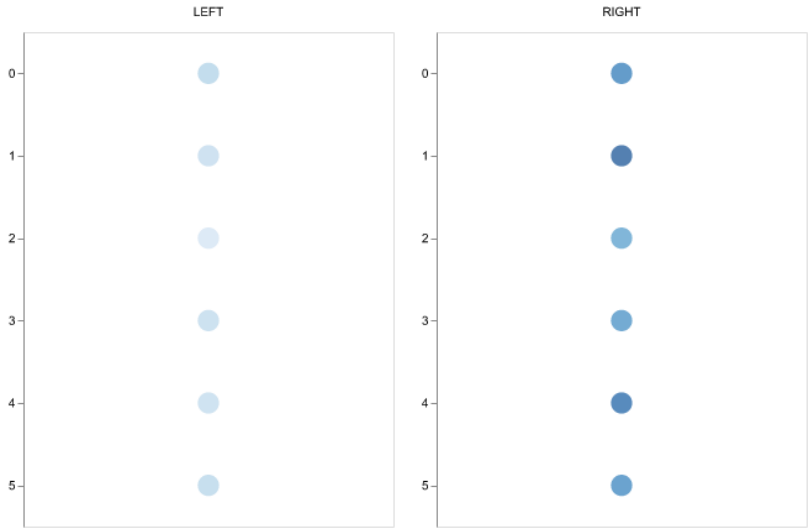

EncQA Question: In which chart are the circles darker on average?

Formatted Text Prompt: Answer using only a single word or letter from the options provided.
In which chart are the circles darker on average?
Options: RIGHT, LEFT

EncQA Question: In which chart are the circles darker on average?

Formatted Text Prompt: Answer using only a single word or letter from the options provided.
In which chart are the circles darker on average?
Options: LEFT, RIGHT

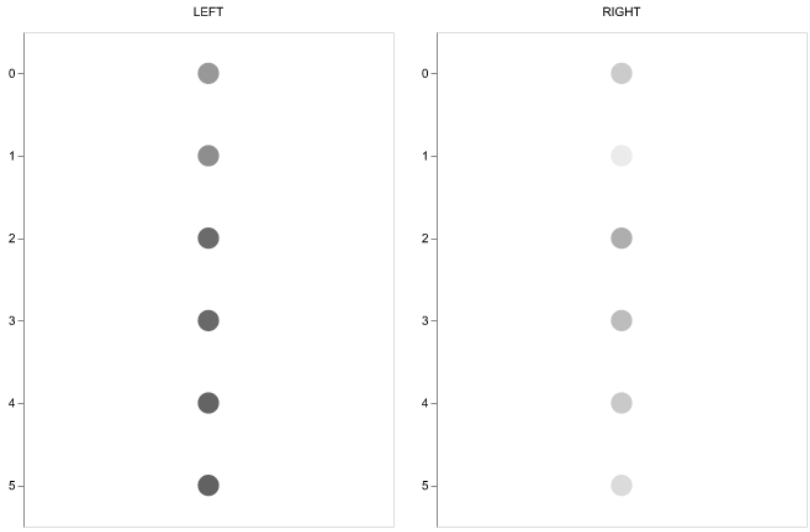


EncQA Question: In which chart are the circles darker on average?

Formatted Text Prompt: Answer using only a single word or letter from the options provided.
In which chart are the circles darker on average?
Options: LEFT, RIGHT

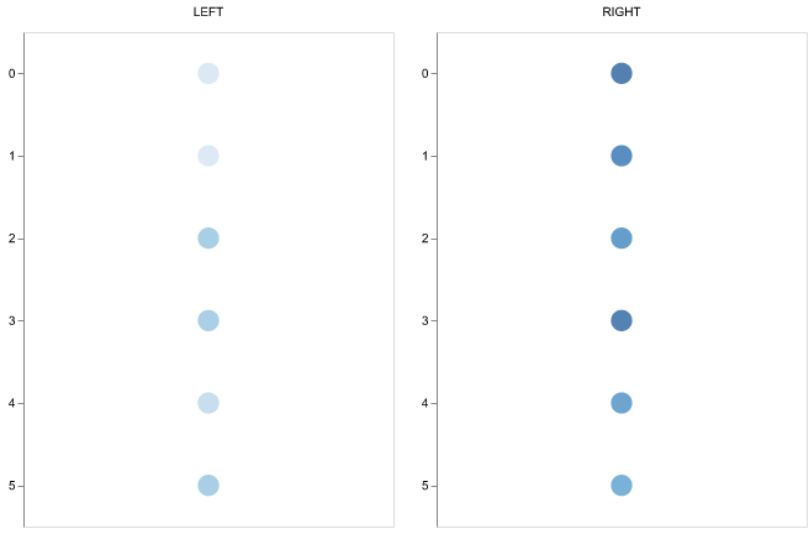


EncQA Question: In which chart are the circles darker on average?

Formatted Text Prompt: Answer using only a single word or letter from the options provided.
In which chart are the circles darker on average?
Options: LEFT, RIGHT

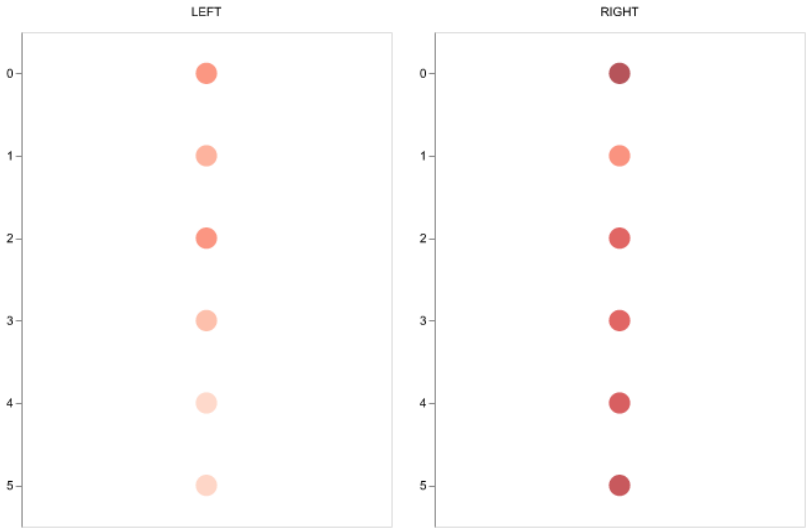


EncQA Question: In which chart are the circles darker on average?

Formatted Text Prompt: Answer using only a single word or letter from the options provided.
In which chart are the circles darker on average?
Options: RIGHT, LEFT

## Task:compute_derived_value_relative Encoding:position

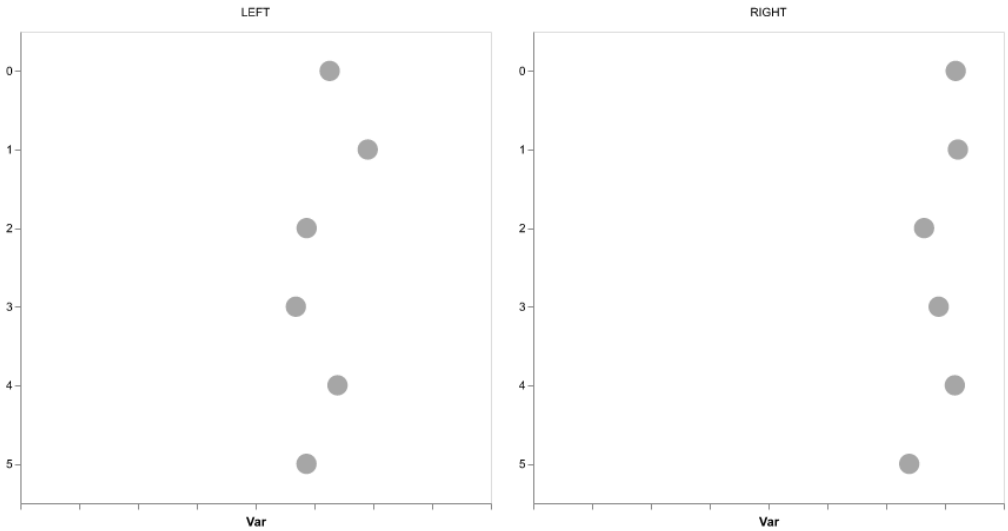


EncQA Question: In which chart are the circles further to the right on average?

Formatted Text Prompt: Answer using only a single word or letter from the options provided.
In which chart are the circles further to the right on average?
Options: RIGHT, LEFT

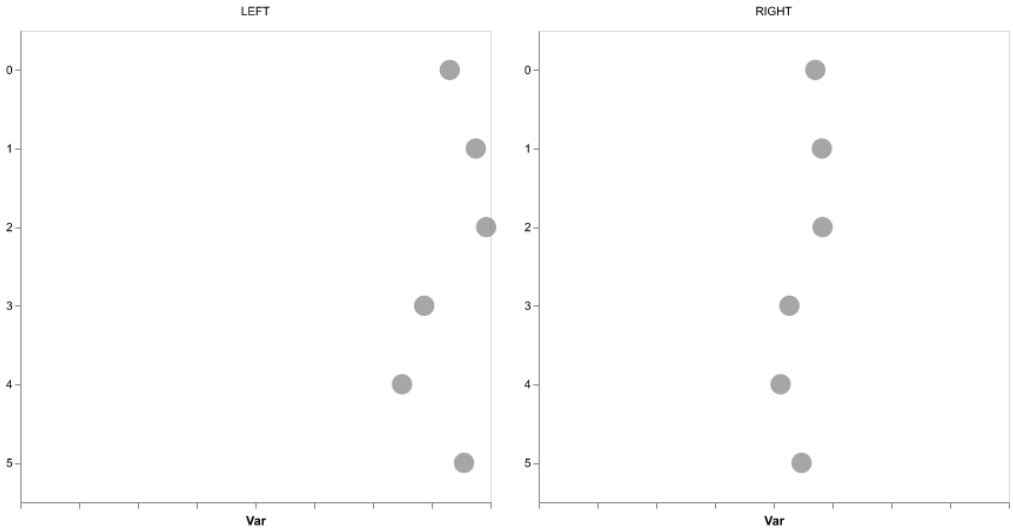


EncQA Question: In which chart are the circles further to the right on average?

Formatted Text Prompt: Answer using only a single word or letter from the options provided.
In which chart are the circles further to the right on average?
Options: RIGHT, LEFT

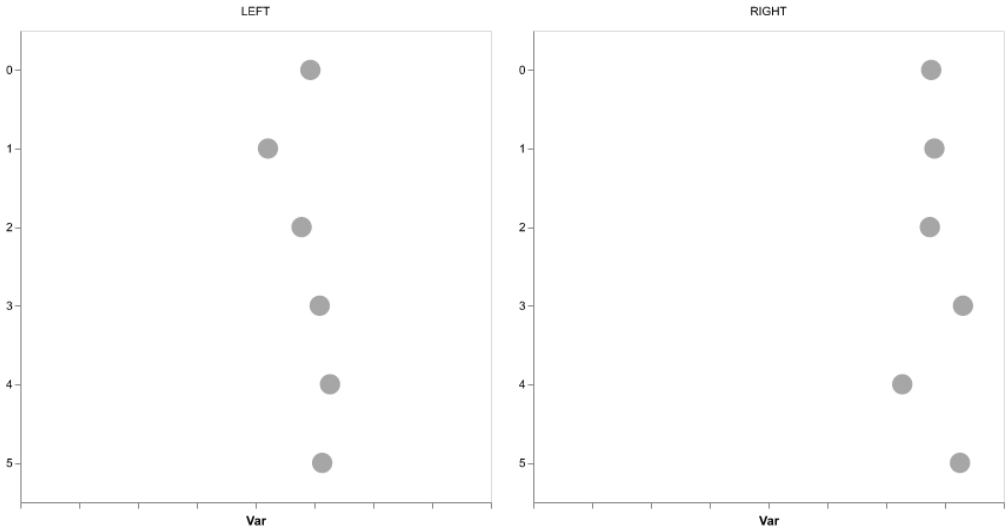


EncQA Question: In which chart are the circles further to the right on average?

Formatted Text Prompt: Answer using only a single word or letter from the options provided.
In which chart are the circles further to the right on average?
Options: LEFT, RIGHT

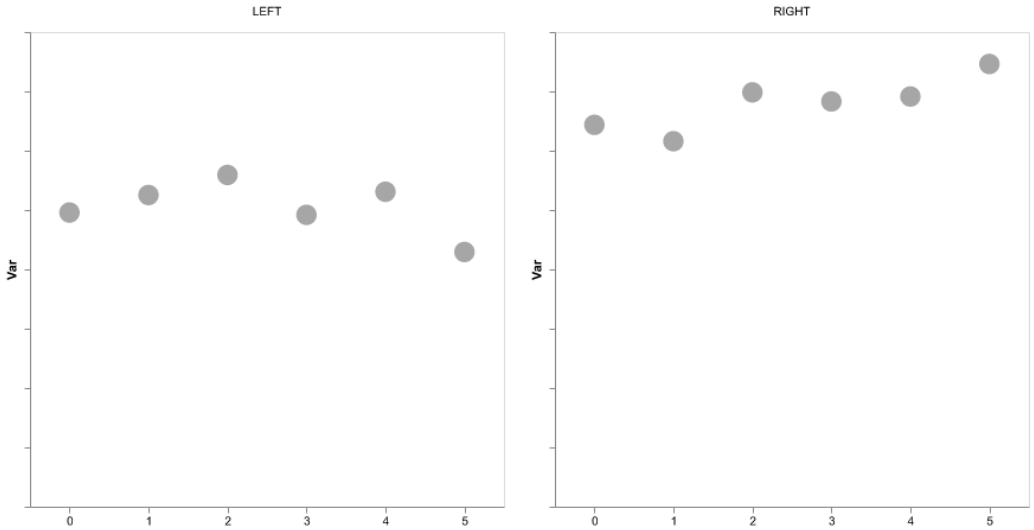


EncQA Question: In which chart are the circles further to the top on average?

Formatted Text Prompt: Answer using only a single word or letter from the options provided.
In which chart are the circles further to the top on average?
Options: RIGHT, LEFT

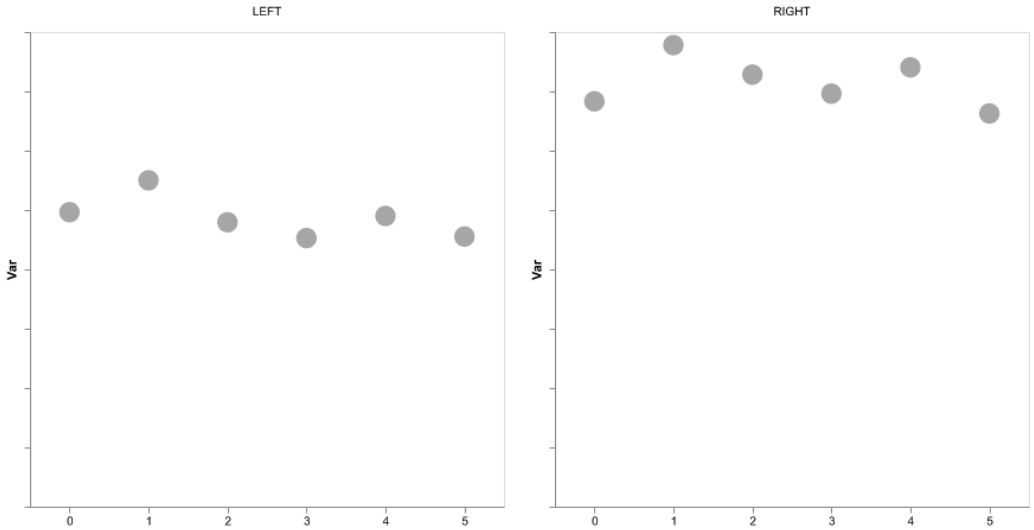


EncQA Question: In which chart are the circles further to the top on average?

Formatted Text Prompt: Answer using only a single word or letter from the options provided.
In which chart are the circles further to the top on average?
Options: RIGHT, LEFT

## Task:compute_derived_value_relative Encoding:area

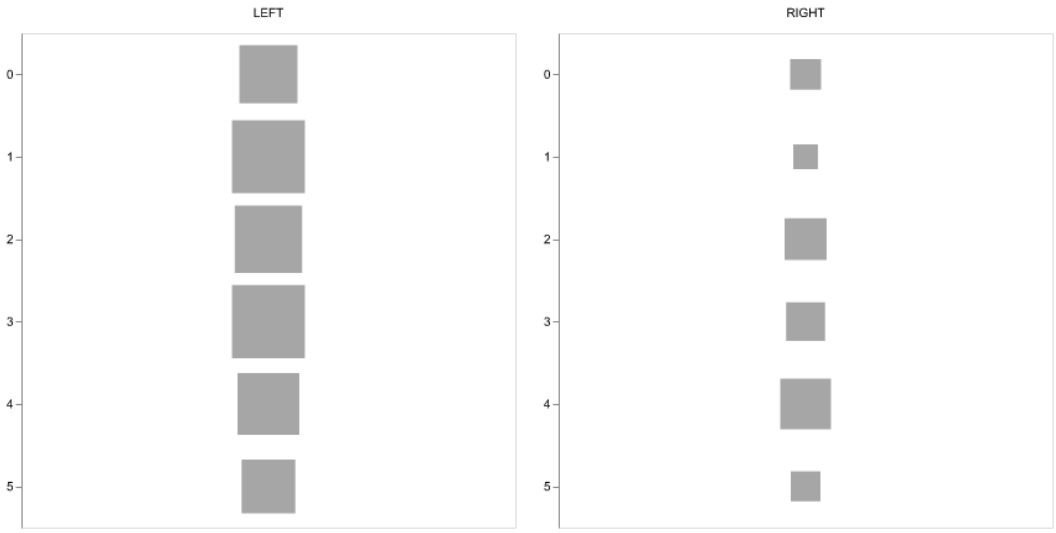


EncQA Question: In which chart are the areas of the squares larger on average?

Formatted Text Prompt: Answer using only a single word or letter from the options provided.
In which chart are the areas of the squares larger on average?
Options: RIGHT, LEFT

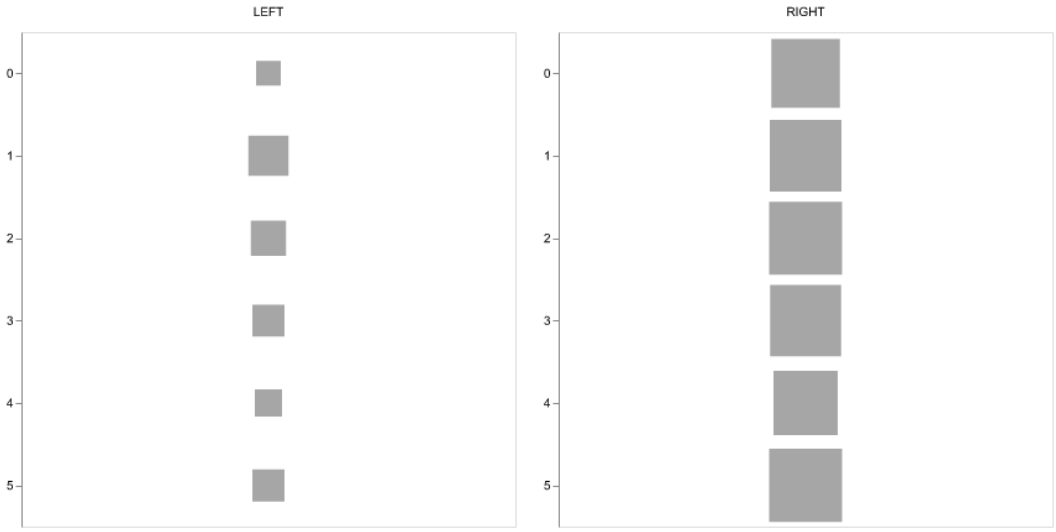


EncQA Question: In which chart are the areas of the squares larger on average?

Formatted Text Prompt: Answer using only a single word or letter from the options provided.
In which chart are the areas of the squares larger on average?
Options: LEFT, RIGHT

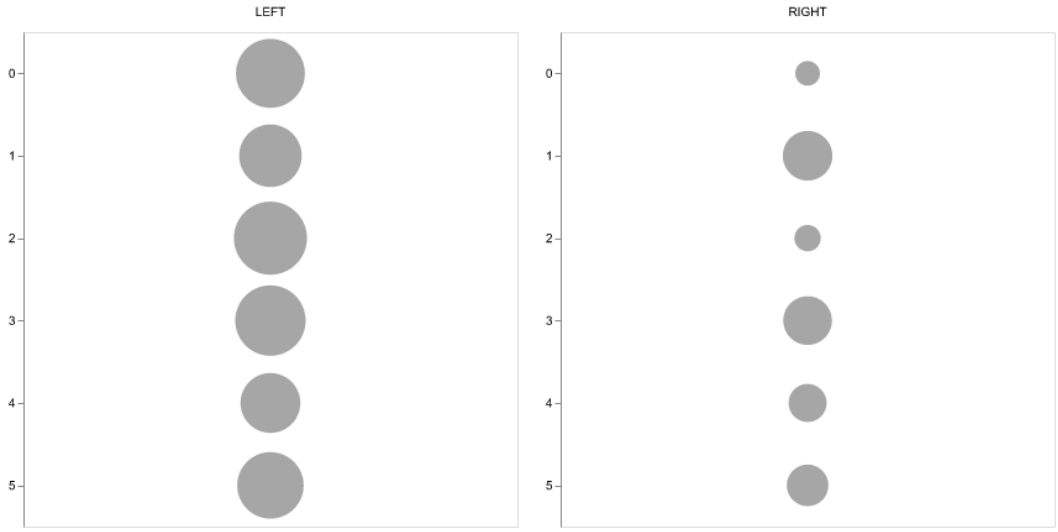


EncQA Question: In which chart are the areas of the circles larger on average?

Formatted Text Prompt: Answer using only a single word or letter from the options provided.
In which chart are the areas of the circles larger on average?
Options: RIGHT, LEFT

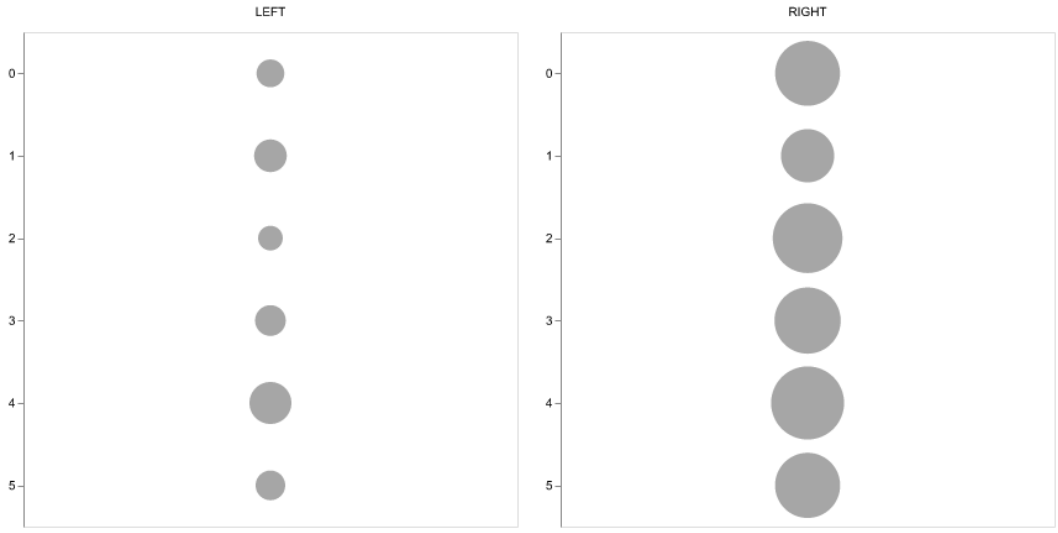

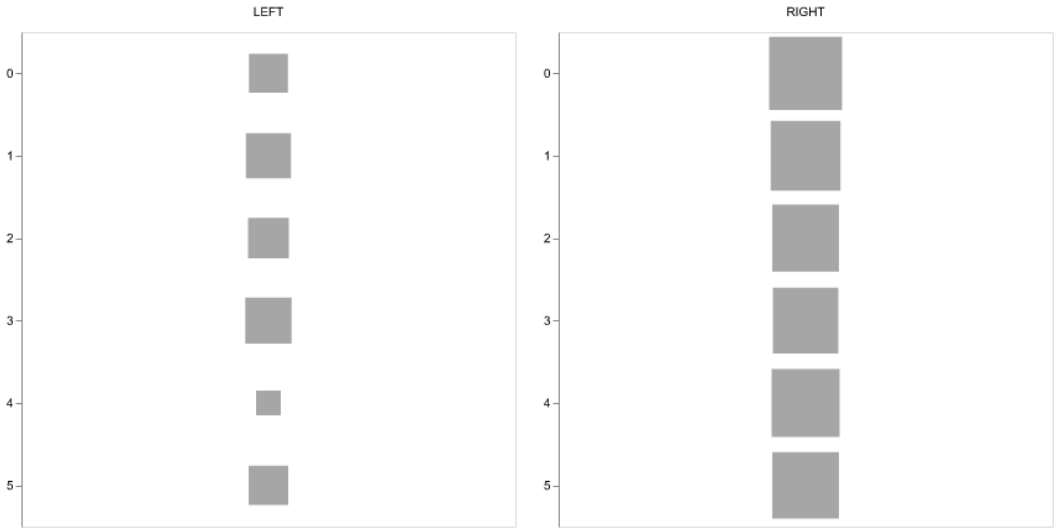

EncQA Question: In which chart are the areas of the circles larger on average?

Formatted Text Prompt: Answer using only a single word or letter from the options provided.
In which chart are the areas of the circles larger on average?
Options: RIGHT, LEFT

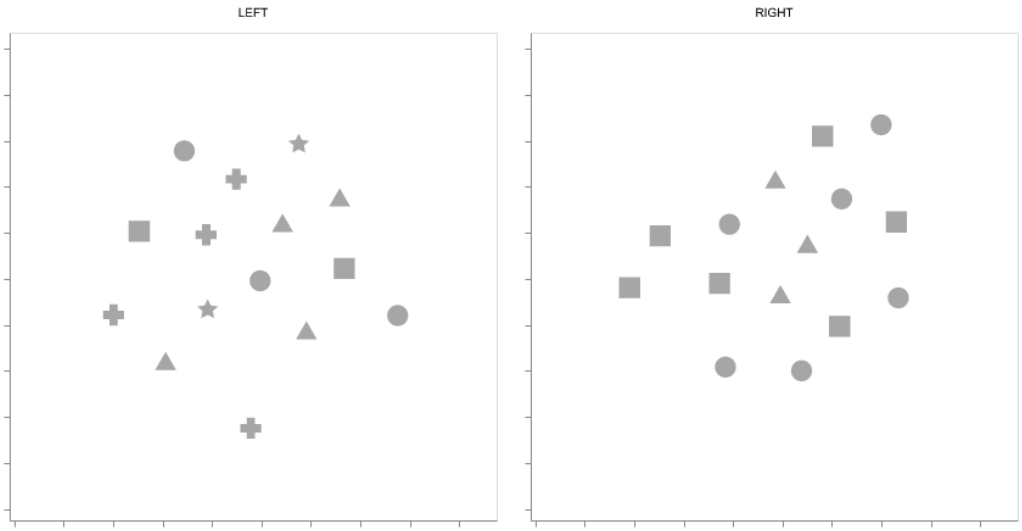

EncQA Question: In which chart are the areas of the squares larger on average?

Formatted Text Prompt: Answer using only a single word or letter from the options provided.
In which chart are the areas of the squares larger on average?
Options: RIGHT, LEFT

## Task:compute_derived_value_relative Encoding:shape

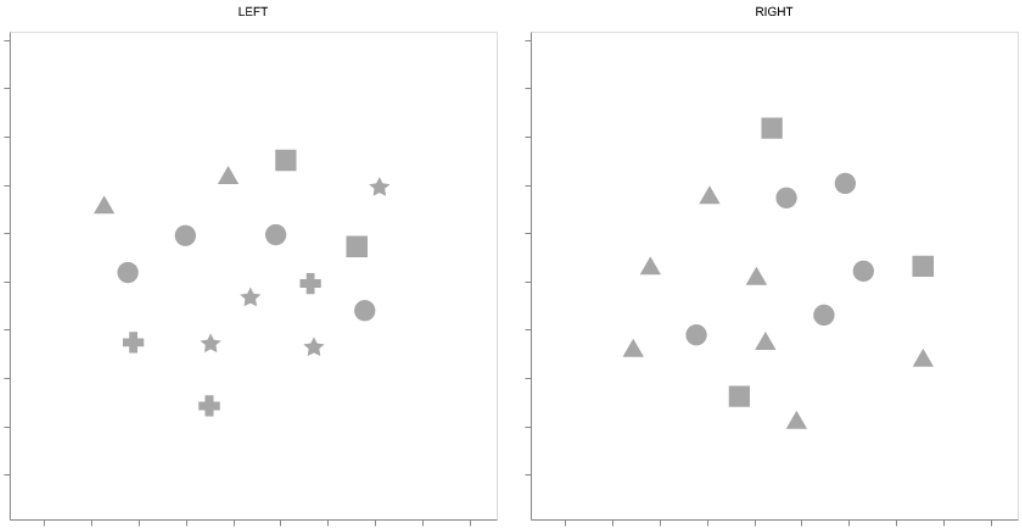

EncQA Question: Which chart has a higher average number of observations per shape?

Formatted Text Prompt: Answer using only a single word or letter from the options provided.
Which chart has a higher average number of observations per shape?
Options: RIGHT, LEFT

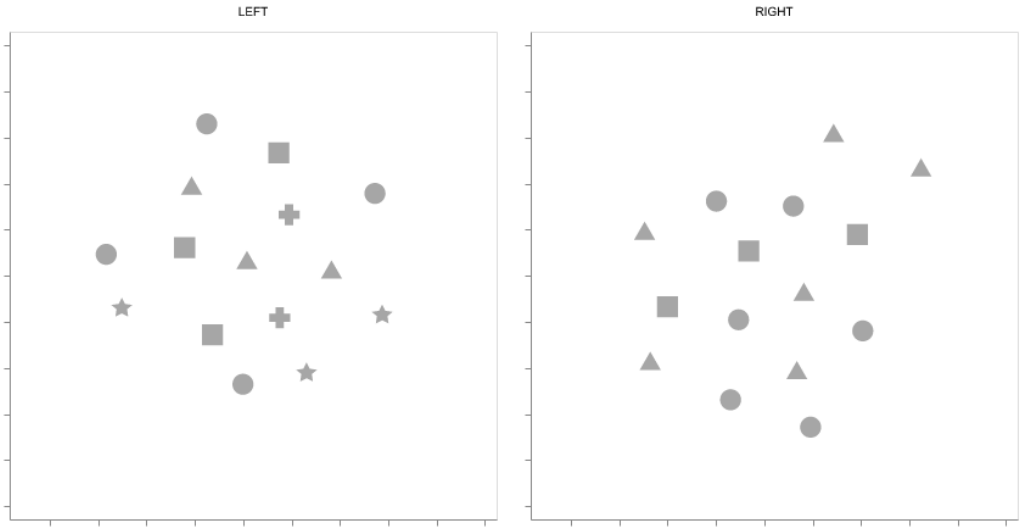

EncQA Question: Which chart has a higher average number of observations per shape?

Formatted Text Prompt: Answer using only a single word or letter from the options provided.
Which chart has a higher average number of observations per shape?
Options: RIGHT, LEFT

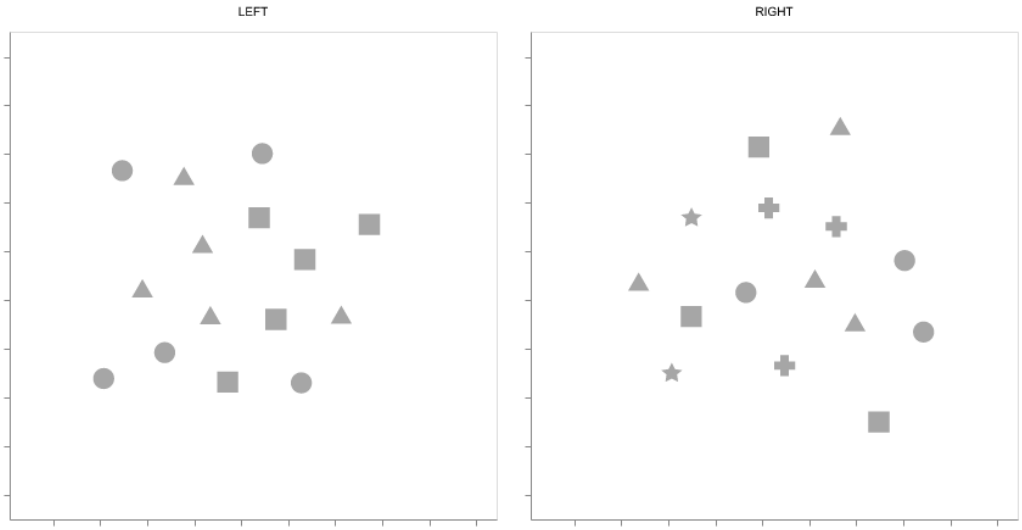

EncQA Question: Which chart has a higher average number of observations per shape?

Formatted Text Prompt: Answer using only a single word or letter from the options provided.
Which chart has a higher average number of observations per shape?
Options: RIGHT, LEFT

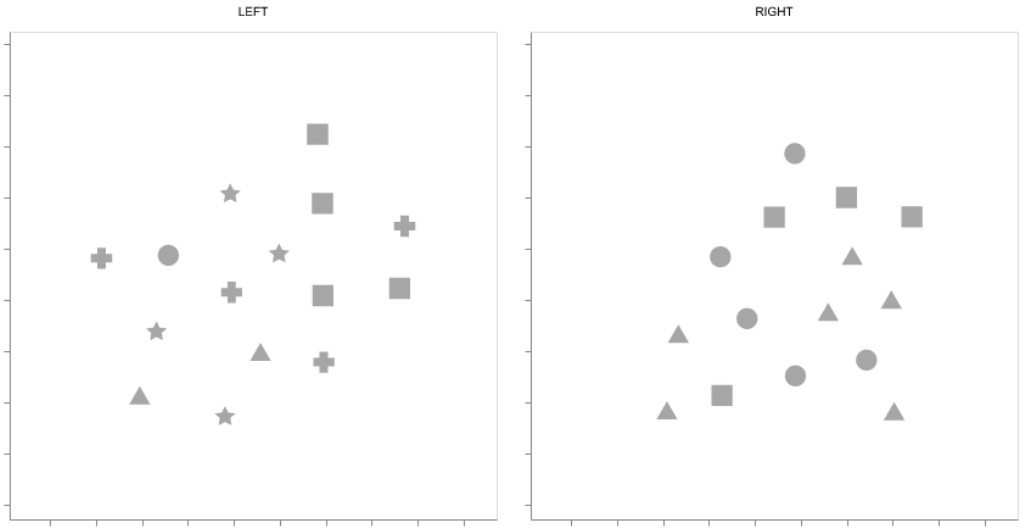

EncQA Question: Which chart has a higher average number of observations per shape?

Formatted Text Prompt: Answer using only a single word or letter from the options provided.
Which chart has a higher average number of observations per shape?
Options: RIGHT, LEFT

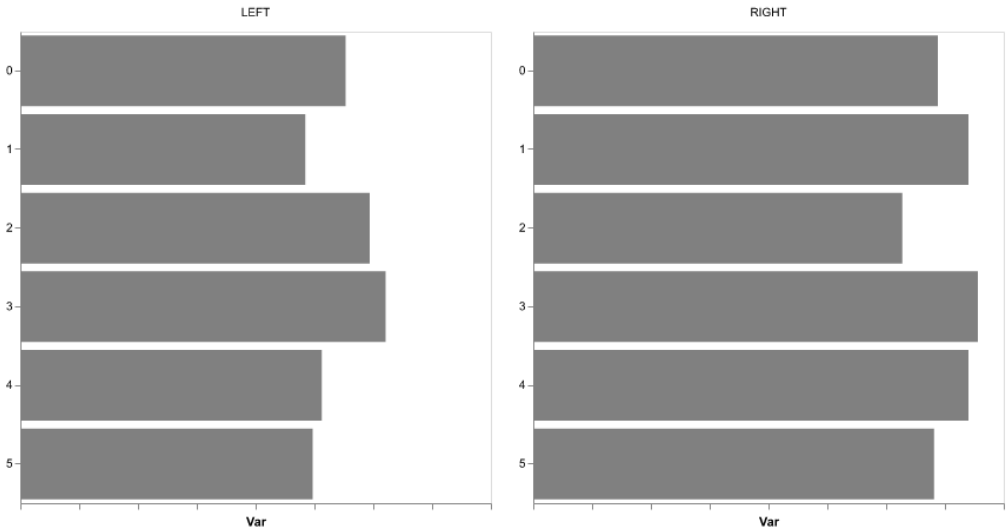

EncQA Question: Which chart has a higher average number of observations per shape?

Formatted Text Prompt: Answer using only a single word or letter from the options provided.
Which chart has a higher average number of observations per shape?
Options: LEFT, RIGHT

## Task:compute_derived_value_relative Encoding:length

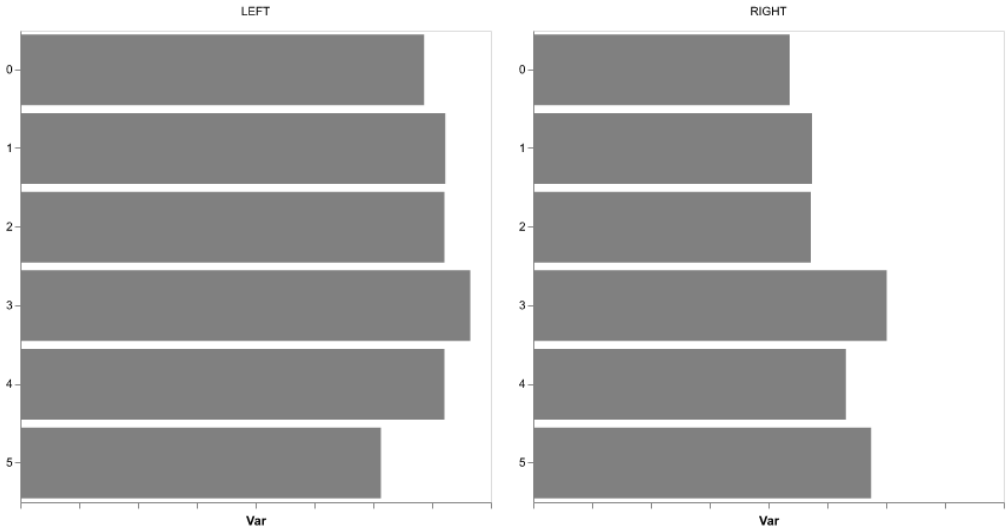

EncQA Question: In which chart are the bars longer on average?

Formatted Text Prompt: Answer using only a single word or letter from the options provided.
In which chart are the bars longer on average?
Options: LEFT, RIGHT

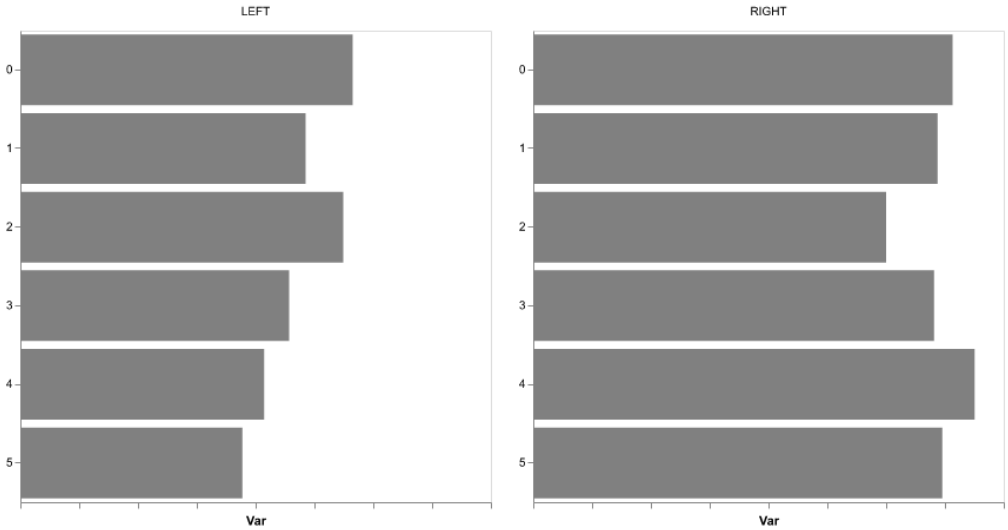

EncQA Question: In which chart are the bars longer on average?

Formatted Text Prompt: Answer using only a single word or letter from the options provided.
In which chart are the bars longer on average?
Options: RIGHT, LEFT

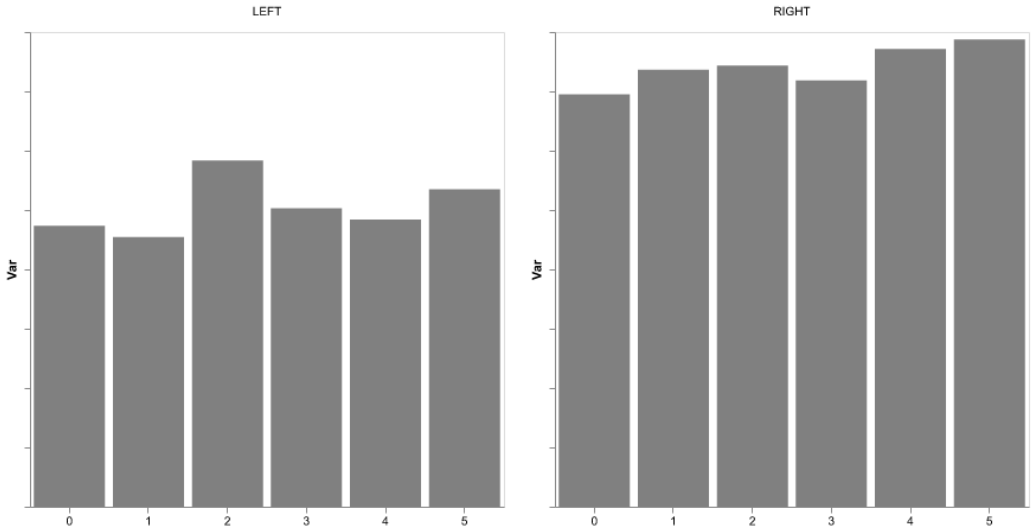

EncQA Question: In which chart are the bars longer on average?

Formatted Text Prompt: Answer using only a single word or letter from the options provided.
In which chart are the bars longer on average?
Options: RIGHT, LEFT

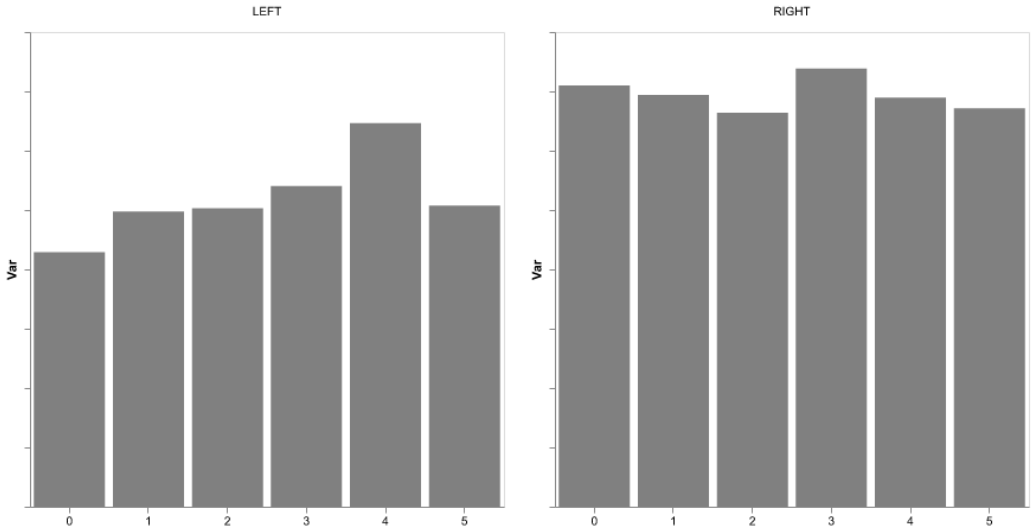

EncQA Question: In which chart are the bars longer on average?

Formatted Text Prompt: Answer using only a single word or letter from the options provided.
In which chart are the bars longer on average?
Options: RIGHT, LEFT

EncQA Question: In which chart are the bars longer on average?

Formatted Text Prompt: Answer using only a single word or letter from the options provided.
In which chart are the bars longer on average?
Options: RIGHT, LEFT