Carrying to the hundreds – 3-digit numbers

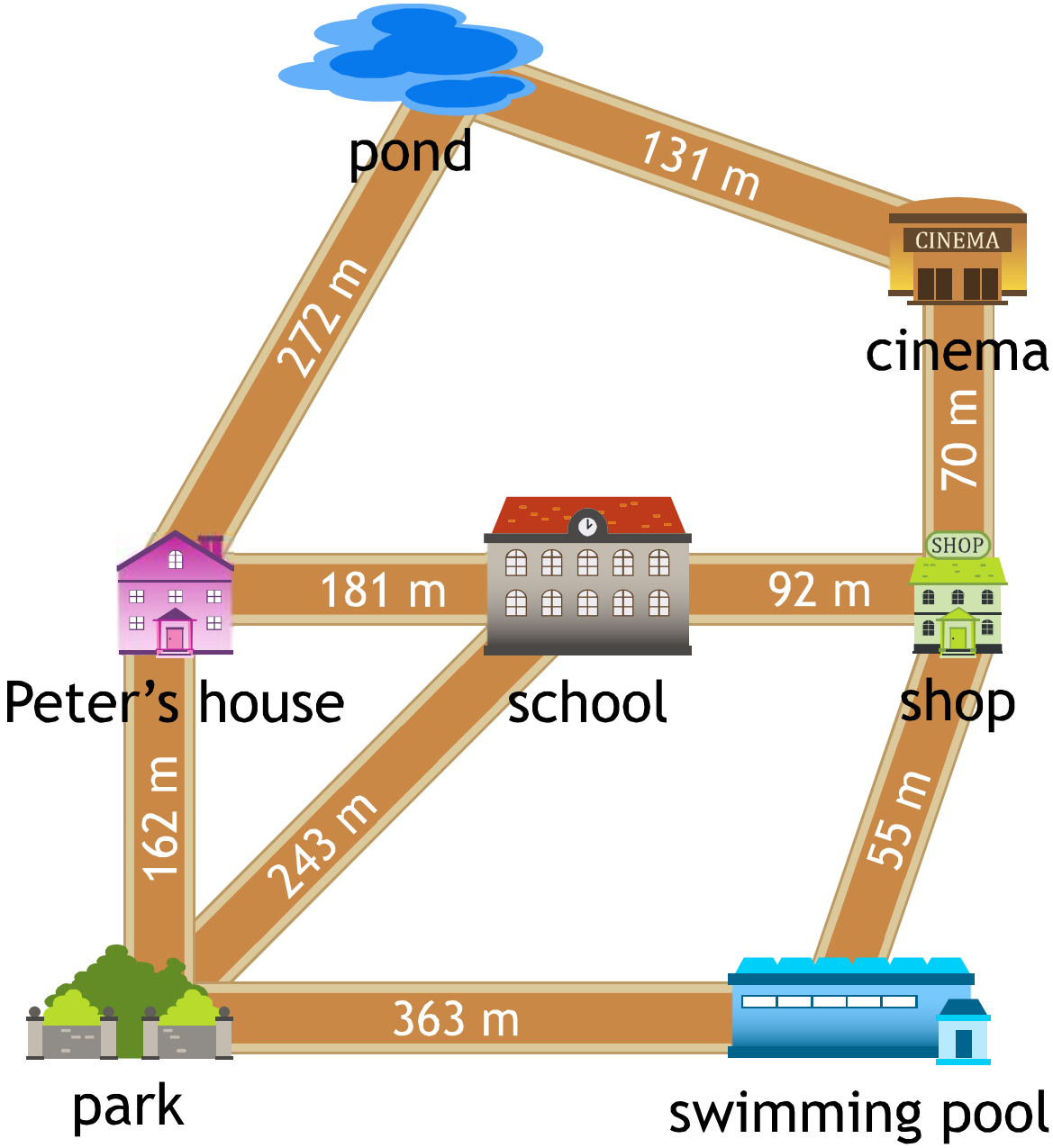

Study the map of the vicinity of Peter's house. Read the questions. Calculate in columns and answer.

Copyright © 2013 Young Digital Planet

Carrying to the hundreds – 3-digit numbers

1. Find two routes that Peter can follow to get from home to the cinema. What are their lengths?

The first route leads through: _____
Length: _____m

The second route leads through: _____
Length: _____m

2. Find two routes that Peter can follow to get from the shop to his home. What are their lengths?

Copyright © 2013 Young Digital Planet

The first route leads through: _____
Length: _____m

The second route leads through: _____
Length: _____m

3. Find two routes that Peter can follow to get from school to the swimming pool. What are their lengths?

The first route leads through: _____
Length: _____m

The second route leads through: _____
Length: _____m

Copyright © 2013 Young Digital Planet