Name: Class:

Count and Color

Color the fruit based on the given numbers

5

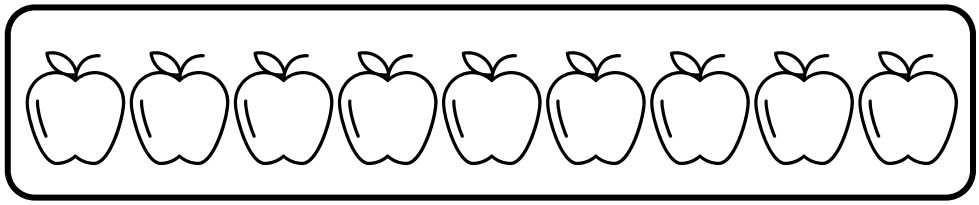

3

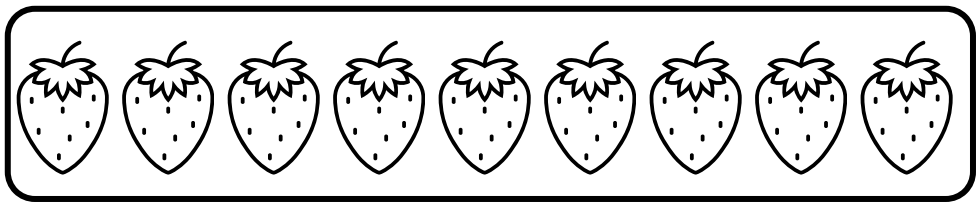

7

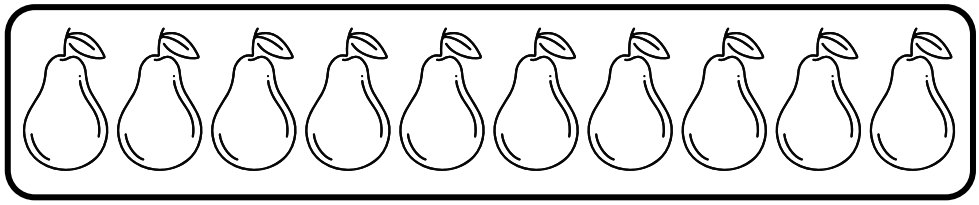

6

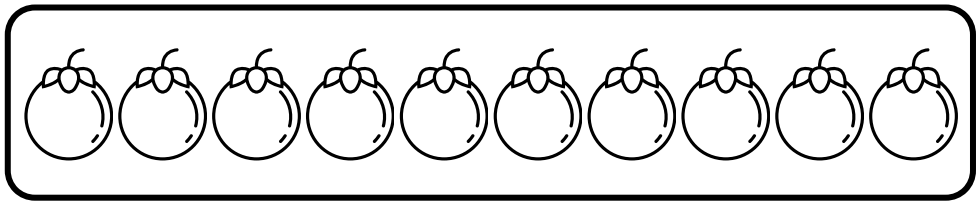

9

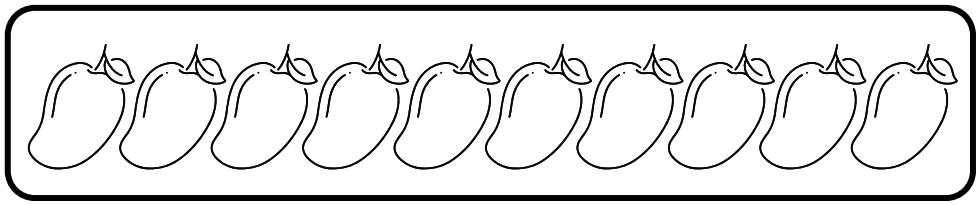

8

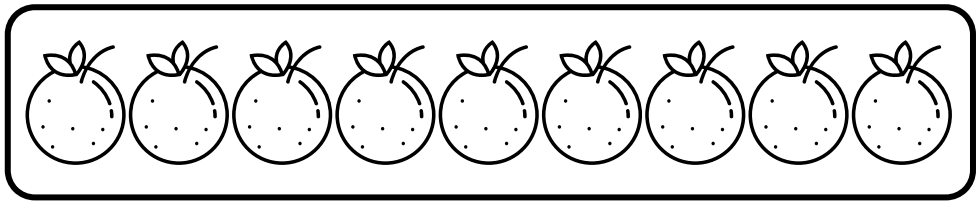

4

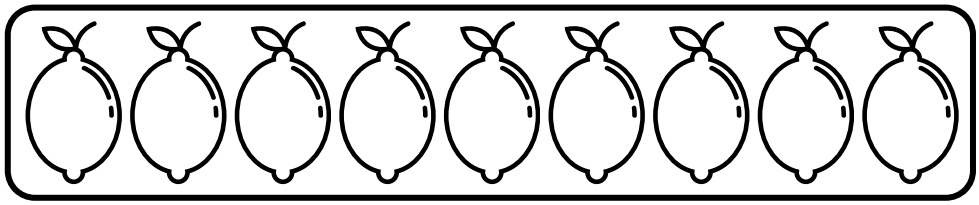

Name: Date:

APPLE MATH

Finish the exercises and write the answer in the apple.

7+1=

1+2=

5+3=

6+2=

2+0=

3+4=

5+0=

3+1=

5+2=

9+0=

4+4=

3+4=

2+4=

5+5=

1+3=

3+1=

4+6=

3+4=

2+6=

3+3=

2+6=

MENTAL MATH

ADDITION AND SUBTRACTION: SET 1

Name: _____ Class: _____

Learning goal: Practice your mental arithmetic skills.

13 − 7 =	12 + 5 =	13 + 9 =
21 − 2 =	12 + 13 =	22 − 7 =
16 − 11 =	11 + 9 =	16 + 8 =
10 − 7 =	3 + 18 =	15 − 6 =
15 − 9 =	23 + 15 =	12 + 19 =
27 − 11 =	7 + 15 =	22 − 5 =
13 − 8 =	31 + 4 =	23 + 4 =
21 − 11 =	15 + 7 =	11 − 7 =
25 − 19 =	32 + 7 =	22 + 9 =
12 − 7 =	13 + 9 =	22 − 4 =
23 − 8 =	3 + 26 =	23 + 6 =
21 − 10 =	5 + 19 =	12 − 8 =

MENTAL MATH

ADDITION AND SUBTRACTION: SET 3

Name: _____ Class: _____

Learning goal: Practice your mental arithmetic skills.

13 + 35 =	23 - 17 =	43 + 19 =
78 + 5 =	43 - 34 =	25 - 16 =
5 + 88 =	36 - 15 =	26 + 18 =
51 + 11 =	81 - 11 =	32 - 26 =
12 + 24 =	25 - 19 =	32 + 17 =
34 + 36 =	37 - 13 =	25 - 15 =
31 + 67 =	63 - 28 =	43 + 14 =
41 + 42 =	72 - 18 =	26 - 12 =
13 + 15 =	45 - 22 =	62 + 52 =
44 + 17 =	92 - 11 =	72 - 34 =
12 + 95 =	23 - 15 =	33 + 16 =
13 + 8 =	25 - 13 =	31 - 18 =

MENTAL MATH

ADDITION AND SUBTRACTION: SET 1

Name: _____ Class: _____

Learning goal: Practice your mental arithmetic skills.

13 − 7 =	12 + 5 =	13 + 9 =
21 − 2 =	12 + 13 =	22 − 7 =
16 − 11 =	11 + 9 =	16 + 8 =
10 − 7 =	3 + 18 =	15 − 6 =
15 − 9 =	23 + 15 =	12 + 19 =
27 − 11 =	7 + 15 =	22 − 5 =
13 − 8 =	31 + 4 =	23 + 4 =
21 − 11 =	15 + 7 =	11 − 7 =
25 − 19 =	32 + 7 =	22 + 9 =
12 − 7 =	13 + 9 =	22 − 4 =
23 − 8 =	3 + 26 =	23 + 6 =
21 − 10 =	5 + 19 =	12 − 8 =

Name: _____ Date: _____

Numbers

Write the numbers in the correct place

NINETEEN	FIFTEEN	TWENTY-THREE	SEVENTEEN
FOURTEEN	TWENTY	EIGHTEEN	TWENTY-FOUR
THIRTEEN	SIXTEEN	TWENTY-TWO	TWENTY-ONE

13	14	15
16	17	18
19	20	21
22	23	24

Name: _____ Date: _____

How many?

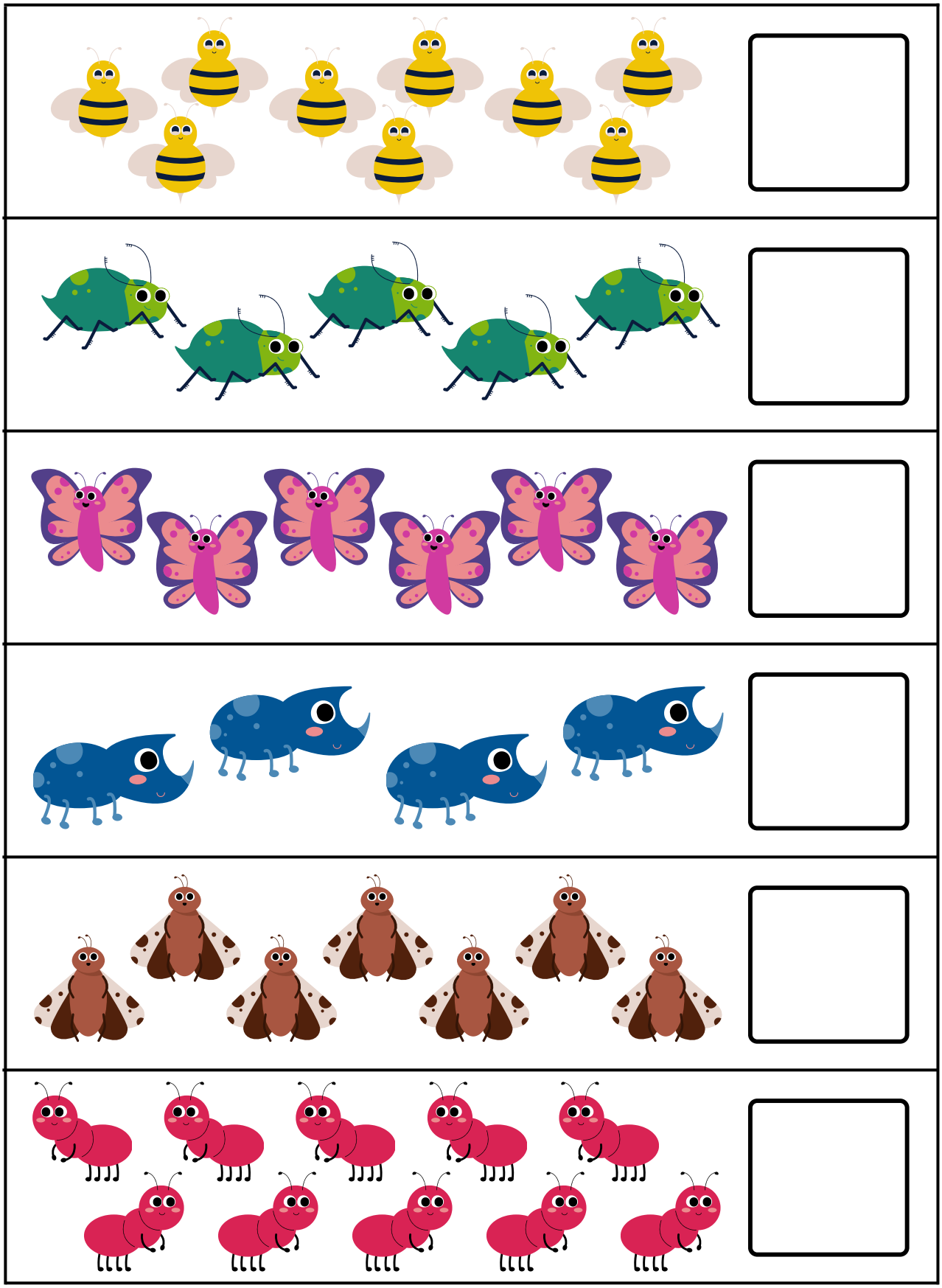

Count the bugs and write the numbers (1–10) in the boxes.

Name: _____ Class: _____

Count and Match

Circle the correct number of images

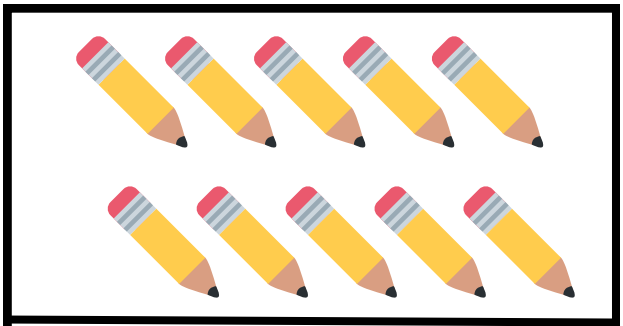

4 7 10

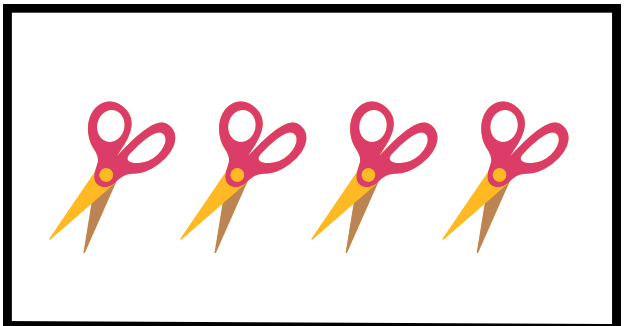

4 6 8

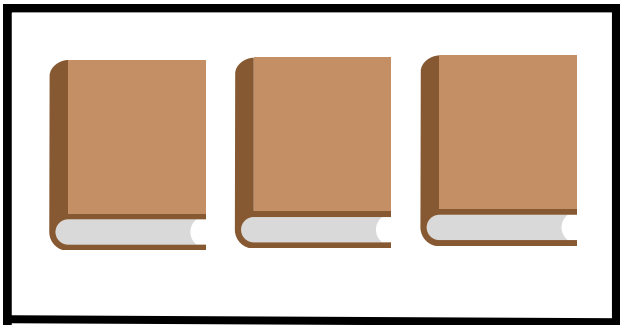

5 3 9

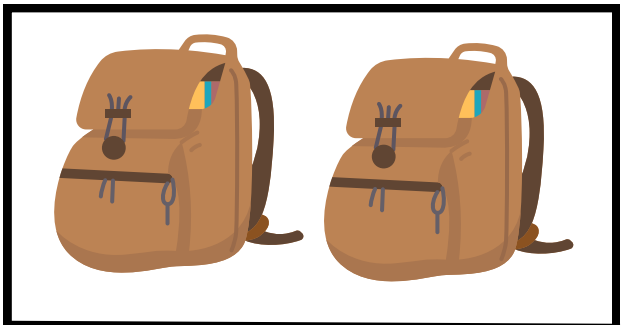

0 1 2

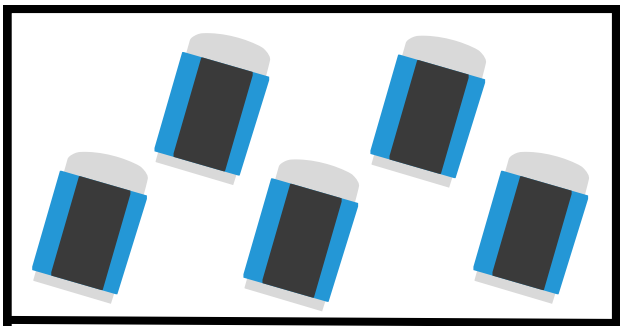

2 9 5

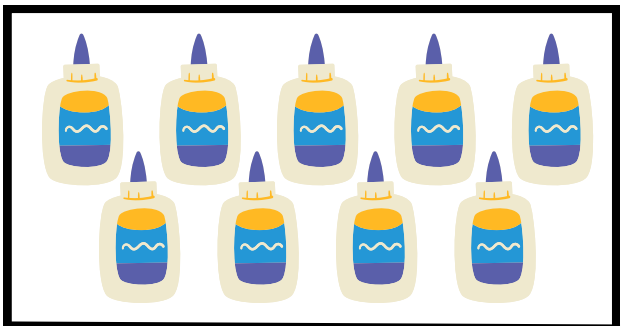

9 5 8

Count and Color

Count the objects and color the correct number.

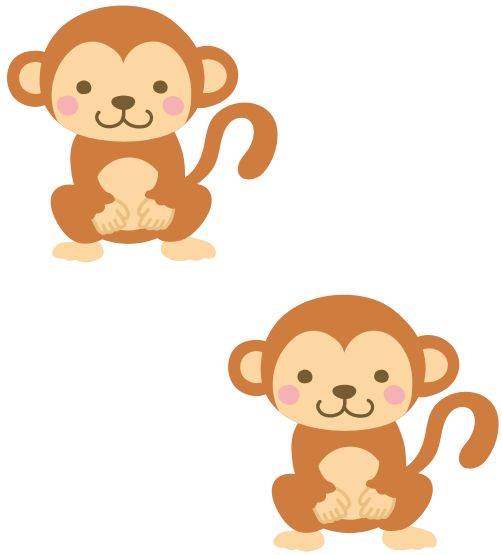	1 2 3	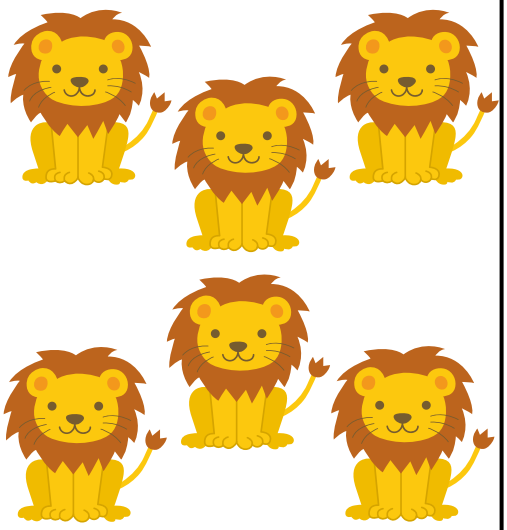	6 7 8
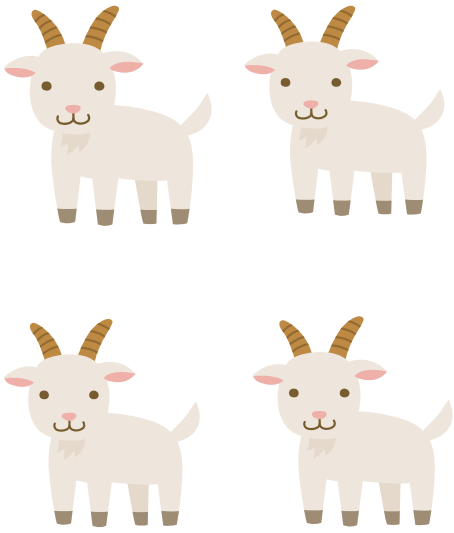	3 4 5	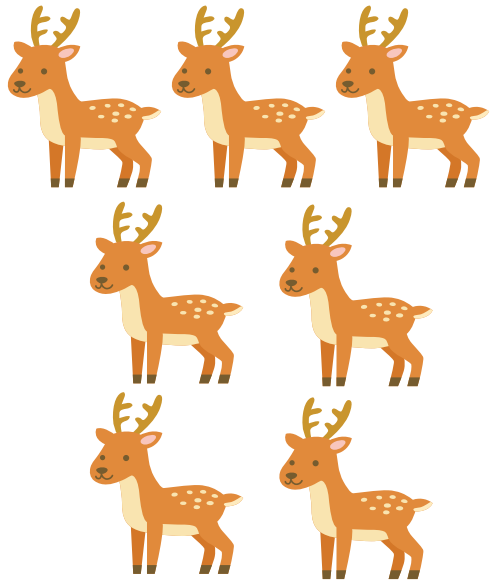	7 8 9
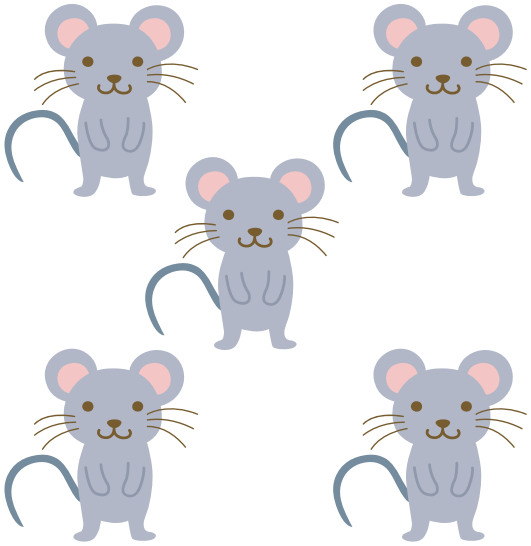	4 5 6	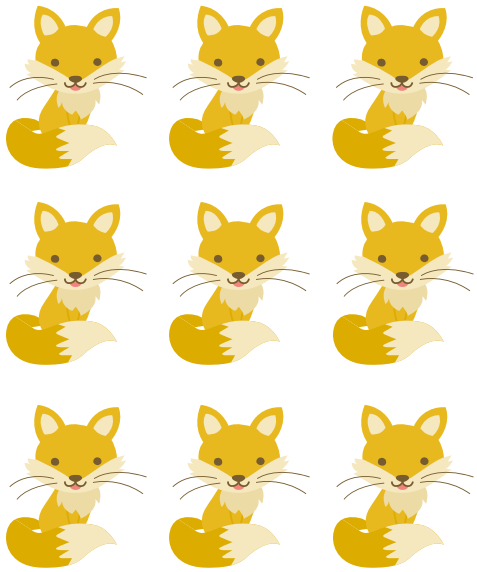	8 9 10