Atlas Mallams

Assignment 4

Question 1

a)

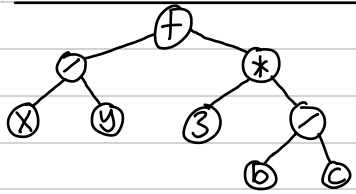

Inorder traversal: x/y + 3 * b/c

b)

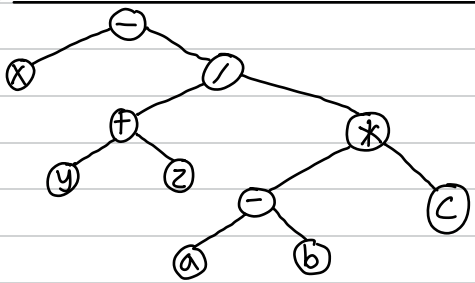

Postorder traversal: x y z + a b − c * / −

c)

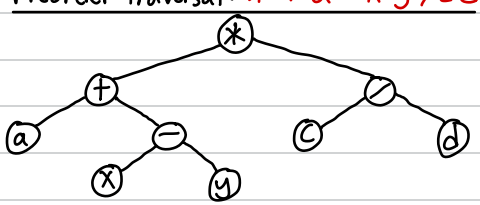

Preorder traversal: * + a − x y / c d

d)

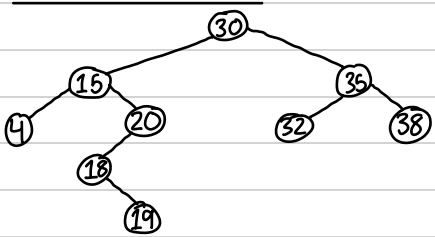

Binary Search Tree

Question 2

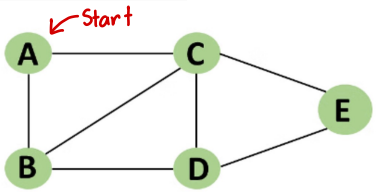

a) Finish order of the depth first search

E, D, C, B, A

b) Visit sequence of the breadth first search

A, B, C, D, E