CS 446 / ECE 449 — Homework 1

your NetID here

Version 1.0

Instructions.

- Homework is due **Tuesday, Feb 7th, at noon CDT**.
- Everyone must submit individually at gradescope under `hw1` and `hw1code`.
- The "written" submission at `hw1` **must be typed**, and submitted in any format gradescope accepts (to be safe, submit a PDF). You may use LaTeX, markdown, google docs, MS word, whatever you like; but it must be typed!
- When submitting at `hw1`, gradescope will ask you to mark out boxes around each of your answers; please do this precisely!
- Please make sure your NetID is clear and large on the first page of the homework.
- Your solution **must** be written in your own words. Please see the course webpage for full academic integrity information. Briefly, you may have high-level discussions with at most 3 classmates, whose NetIDs you should place on the first page of your solutions, and you should cite any external reference you use; despite all this, your solution must be written in your own words.
- We reserve the right to reduce the auto-graded score for `hw1code` if we detect funny business (e.g., your solution lacks any algorithm and hard-codes answers you obtained from someone else, or simply via trial-and-error with the autograder).
- When submitting to `hw1code`, only upload `hw1.py` and `hw1_utils.py`. Additional files will be ignored.

Version History.

1.0 Initial Version.

1. Principal Component Analysis

(a) For each of the following statements, specify whether the statement is true or false. If you think the statement is wrong, explain in 1 to 2 sentences why it is wrong.

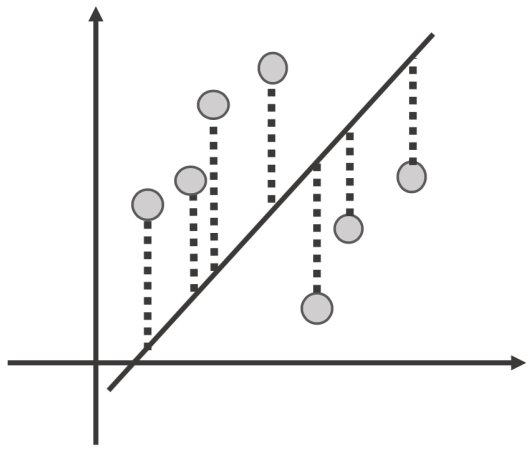

- True or False: As shown in the figure below, PCA seeks a subspace such that the sum of all the vertical distance to the subspace (the dashed line) is minimized.

- True or False: PCA seeks a projection that best represents the data in a least-squares sense.
- True or False: PCA seeks a linear combination of variables such that the maximum variance is extracted from the variables.
- True or False: The principal components are not necessarily orthogonal to each other.

(b) Recall that PCA finds a direction w in which the projected data has highest variance by solving the following program:

$$\max_{w:||w||^2=1} w^T \Sigma w. \tag{1}$$

Here, Σ is a covariance matrix. You are given a dataset of two 2-dimensional points $(1, 3)$ and $(4, 7)$. Draw the two data points on the 2D plane. What is the first principal component w of this dataset?

(c) Now you are given a dataset of four points $(2, 0)$, $(2, 2)$, $(6, 0)$ and $(6, 2)$. Draw the four data points on the 2D plane. Given this dataset, what is the dimension of the covariance matrix Σ in Eq. (1)? Also, explicitly write down the values of Σ given the dataset.

(d) What is the optimal w and the optimal value of the program in Eq. (1) given

$$\Sigma = \begin{bmatrix} 12 & 0 & 0 & 0 \\ 0 & 6 & 0 & 0 \\ 0 & 0 & 20 & 0 \\ 0 & 0 & 0 & 10 \end{bmatrix}.$$

2. K-Means 1

(a) Mention if K-Means is a supervised or an un-supervised method and state the reason.

(b) Assume that you are trying to cluster data points x_i for $i \in \{1, 2, \ldots, D\}$ into K clusters each with center μ_k where $k \in \{1, 2, \ldots, K\}$. The objective function for doing this clustering involves minimization of the Euclidean distance between the points and the cluster centers. It is given by

$$\min_{\mu} \min_{r} \sum_{i \in D} \sum_{k=1}^{K} \frac{1}{2} r_{ik} \|x_i - \mu_k\|_2^2.$$

How do you ensure hard assignment of one data point to one and only one cluster at a given time?

Hint: By hard assignment we mean that you are 100 % sure that a point either belongs or doesn't belong to a cluster.

(c) How does your answer to part b change if we want to obtain a soft assignment instead?

Hint: By soft assignment we mean that a point belongs to a cluster with some probability.

(d)

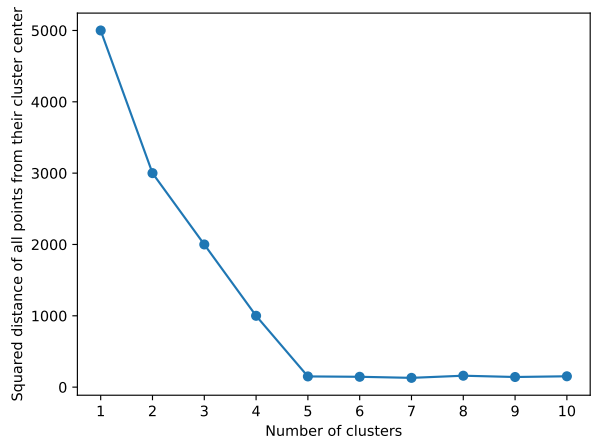

Looking at the following plot, what is the best choice for the number of clusters?

(e)

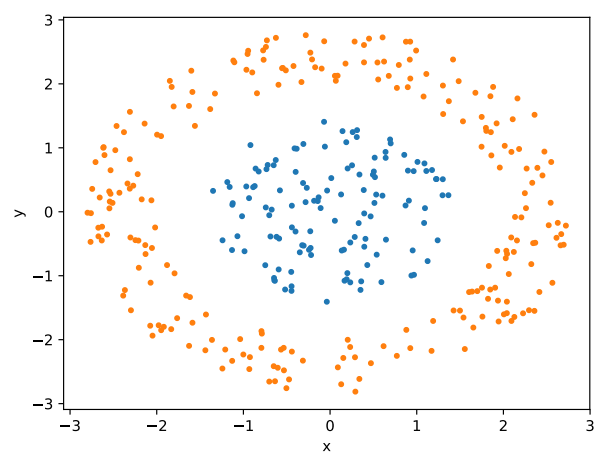

Would K-Means be an efficient algorithm to cluster the following data? Explain your answer in a couple of lines.

3. K-Means 2

We are given a dataset $\mathcal{D} = \{(x)\}$ of 2d points $x \in \mathbb{R}^2$ which we are interested in partitioning into K clusters, each having a cluster center μ_k ($k \in \{1, \ldots, K\}$) via the k-Means algorithm. This algorithm optimizes the following cost function:

$$\min_{\mu_k, r} \sum_{x \in \mathcal{D}, k \in \{1,\ldots,K\}} \frac{1}{2} r_{x,k} \|x - \mu_k\|_2^2 \qquad \text{s.t.} \quad \begin{cases} r_{x,k} \in \{0,1\} & \forall x \in \mathcal{D}, k \in \{1, \ldots, K\} \\ \sum_{k \in \{1,\ldots,K\}} r_{x,k} = 1 & \forall x \in \mathcal{D} \end{cases} \tag{2}$$

(a) What is the domain for μ_k?

(b) Given fixed cluster centers μ_k $\forall k \in \{1, \ldots, K\}$, what is the optimal $r_{x,k}$ for the program in Eq. 2? Provide a reason?

(c) Given fixed $r_{x,k}$ $\forall x \in \mathcal{D}, k \in \{1, \ldots, K\}$, what are the optimal cluster centers μ_k $\forall k \in \{1, \ldots, K\}$ for the program in Eq. 2?

Hint: Reason by first computing the derivative w.r.t μ_k.

(d) Using Pseudo-code, sketch the algorithm which alternates the aforementioned two steps. Is this algorithm guaranteed to converge and why? Is this algorithm guaranteed to find the global optimum? What is the reason?

Hint: you can provide a counter-example to invalidate a statement.

(e) Please implement the aforementioned two steps. For the given dataset, after how many updates does the algorithm converge, what cost function value does it converge to and what are the obtained cluster centers? Visualize clusters at each step and attach the plots here. Please at least report numbers with one decimal point.

Remark: how we count updates: when computing a set of new centroids from initialization, we call this one update.

Hint: You may find `hw1_utils.vis_cluster` useful.

4. Gaussian Mixture Models

Consider a Gaussian mixture model with K components ($k \in \{1, \ldots, K\}$), each having mean μ_k, variance σ_k^2, and mixture weight π_k. Further, we are given a dataset $\mathcal{D} = \{x_i\}$, where $x_i \in \mathbb{R}$. We use $z_i = \{z_{ik}\}$ to denote the latent variables.

(a) What is the log-likelihood of the data according to the Gaussian Mixture Model (use μ_k, σ_k, π_k, K, x_i, and $\mathcal{D}$)?

(b) Assume $K = 1$, find the maximum likelihood estimate for the parameters (μ_1, σ_1^2, π_1).

(c) What is the probability distribution on the latent variables, i.e., what is the distribution $p(z_{i,1}, z_{i,2}, \cdots, z_{i,K})$ underlying Gaussian mixture models. Also give its name.

(d) For general K, what is the posterior probability $p(z_{ik} = 1|x_i)$? To simplify, wherever possible, use $\mathcal{N}(x_i|\mu_k, \sigma_k)$, a Gaussian distribution over $x_i \in \mathbb{R}$ having mean μ_k and variance σ_k^2.

(e) How are k-Means and Gaussian Mixture Model related? (There are three conditions)
Hint: Think of variance, π_k, and hard/soft assignment.

(f) Show that:

$$\lim_{\epsilon \to 0} -\epsilon \log \sum_{k=1}^{K} \exp\left(-F_k/\epsilon\right) = \min_k F_k, \quad \epsilon \in \mathbb{R}^+$$

Hint: Use l'Hopital's rule.

(g) Consider the modified Gaussian Mixture Model objective:

$$\min_{\mu} - \sum_{x_i \in \mathcal{D}} \epsilon \log \sum_{k=1}^{K} \exp\left(-(x_i - \mu_k)^2/\epsilon\right).$$

Conclude that the objective for k-Means is the 0-temperature limit of Gaussian Mixture Model.
Hint: Let $F_k = (x - \mu_k)^2$ and apply the equation you proved in (f).