Mathematical Modelling

APM348 Slides

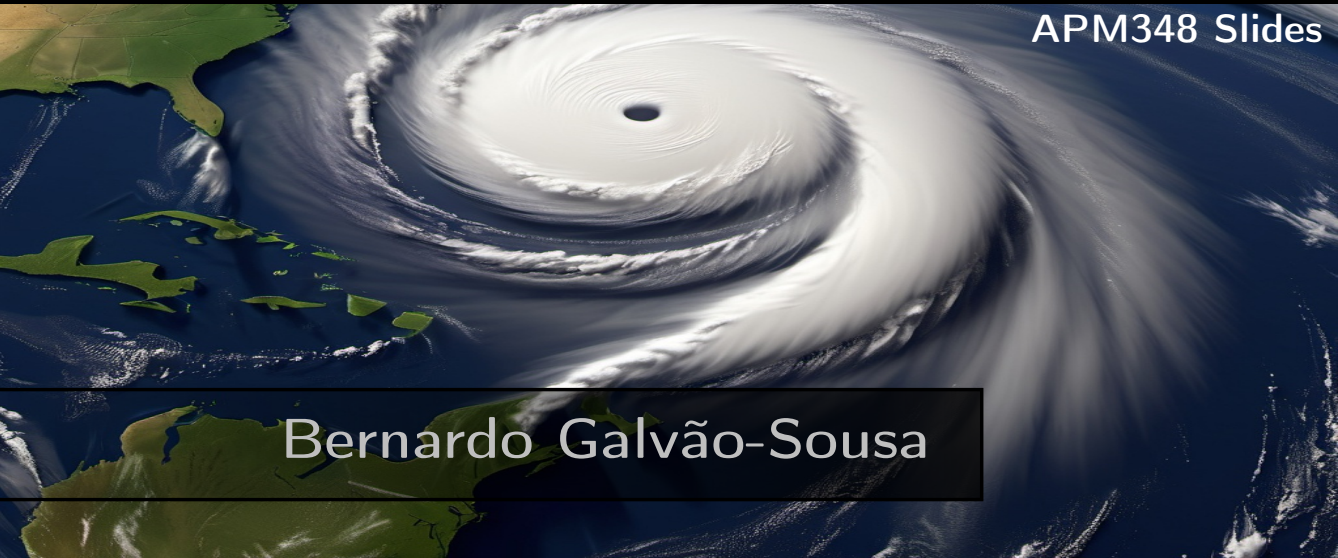

Bernardo Galvão-Sousa

Exercise 1

1.1 What is modelling?

© *Bernardo Galvão-Sousa, 2026*

1.2 Modelling Procedure – DABAR[a]

Step 1. **D**efine the problem

Step 2. make **A**ssumptions

Step 3. **B**uild a model

Step 4. **A**ssess the model

Step 5. **R**eport results

[a] based on the https://m3challenge.siam.org/wp-content/uploads/siam-guidebook-final-press.pdf.

© *Bernardo Galvão-Sousa, 2026*

1.3 Course topics:

- Optimization models: `Weeks 1 - 4`
- Dynamical models: `Weeks 5 - 9`
- Probability models: `Weeks 10 - 11`

© *Bernardo Galvão-Sousa, 2026*

Optimization Models

© Bernardo Galvão-Sousa, 2026

Optimization Problem[a]**.** A pig weighting 90 kg gains 3 kg per day and cost 45 cents a day to keep. The market price for pigs is 65 cents/kg, but is falling at 1 cent per day. When should the pig be sold?

[a] Adapted from "Mathematical Modelling" by Meerschaert.

Introduce variables:

- $t =$ time at which the pig is sold (in days)
- $w =$ weight of the pig (in kg)
- $m =$ market price of a pig (in \$/kg)
- $C =$ cost of keeping the pig (in \$)
- $R =$ revenue from selling the pig (in \$)
- $P =$ profit from the sale of the pig (in \$)

2.1 Which of these variables depend on t? Based on the statement, what do we know about their values?

2.2 What is our goal?

2.3 Solve the problem.

2.4 Answer the question: when should the pig be sold and what is the profit?

© Bernardo Galvão-Sousa, 2026

Parameter Sensitivity.
Parameter sensitivity is a measure of how a model's response is affected by its parameters.
We quantify the **sensitivity** for the model output x and model parameter p by

$$S(x,p) = \frac{\partial x}{\partial p} \cdot \frac{p}{x},$$

which is dimensionless.

Example: If the time to sell or the profit depends strongly on a parameter, then the model is not very useful. If the model said to sell at $t = 1$ if the daily maintenance cost changed to 46 cents, then the recommendation would be very suspect!

2.5 Let $(t^\star, P^\star)$ be the optimal values found before.

What is the sensitivity of P over the parameter c_d = the daily maintenance cost of keeping a pig?

2.6 Is $S(P^\star, c_d)$ positive/negative? What does that mean? Does that make sense?

2.7 What is the sensitivity of P over the parameter m_0 = the initial market price of a pig (in \$/kg)?

2.8 Is $S(P^\star, m_0)$ positive/negative? What does that mean? Does that make sense?

© Bernardo Galvão-Sousa, 2026

Robustness. How do the results depend on the assumptions?

We assumed:

- a linear increase in weight of the pig
- a linear decrease in the price of the pig

What happens if these were nonlinear? The prediction of prices is notoriously uncertain.

Prices are often modelled as stochastic processes (like Brownian motion). This would necessitate a different modelling approach.

In particular, we might then want to maximize the expected (average) profit. But if the variance is very large, then the farmer might prefer a lower expected profit if that means lowering the risk (variance). The farmer might consider maximizing the expected profit with a constraint on the variance of the profit.

© *Bernardo Galvão-Sousa, 2026*

Exercise 3

A manufacturer of lawn furniture makes two types of chairs, one with a wood frame and the other with an aluminum frame. The wood frame chair costs \$18 per unit to manufacture and aluminum frame chair costs \$10 per unit to manufacture. The company operates in a market where the number of units that can be sold depends on price. It is estimated that in order to sell x units per day of the wood chair and y units per day of the aluminum chair, the selling price cannot exceed $10 + 31x^{-0.5} + 1.3y^{-0.2}$ dollars per unit for the wood chair and $5 + 15y^{-0.4} + 0.8x^{-0.08}$ dollars per unit for the aluminum chair.

Let us first investigate the selling price model for **one type** of chair.

- Define $p(x) =$ price of a *plastic* chair so that x *plastic* chairs are sold per day.

3.1 As more *plastic* chairs are sold in the market: $x \to \infty$, what do you expect will happen to the selling price?

3.2 As *plastic* chairs become scarce: $x \to 0^+$, what happens to the price?

3.3 What family of functions for $p(x)$ satisfies both these conditions?

© Bernardo Galvão-Sousa, 2026

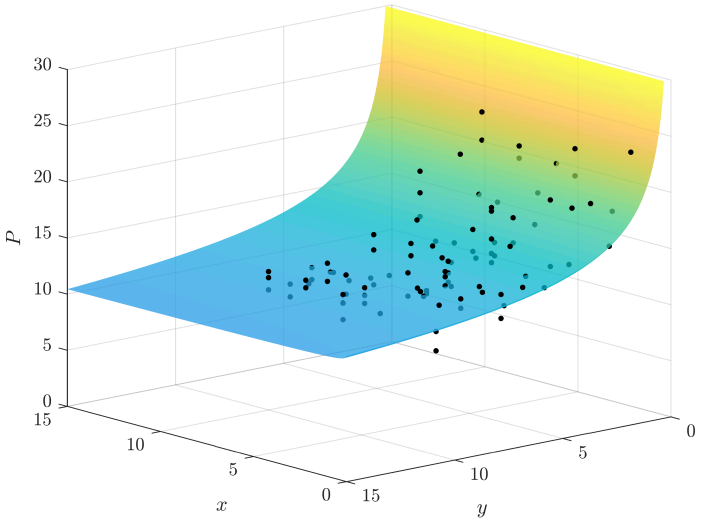

Historical prices and fitting surface $p = f(x, y)$.

© Bernardo Galvão-Sousa, 2026

Exercise 4

A manufacturer of lawn furniture makes two types of chairs, one with a wood frame and the other with an aluminum frame. The wood frame chair costs \$18 per unit to manufacture and aluminum frame chair costs \$10 per unit to manufacture. The company operates in a market where the number of units that can be sold depends on price. It is estimated that in order to sell x units per day of the wood chair and y units per day of the aluminum chair, the selling price cannot exceed $10 + 31x^{-0.5} + 1.3y^{-0.2}$ dollars per unit for the wood chair and $5 + 15y^{-0.4} + 0.8x^{-0.08}$ dollars per unit for the aluminum chair.

4.1 We want to maximize the manufacturer's profit. What is the function to maximize?

4.2 This is a two-dimensional function, so we need to solve the system

$$\frac{\partial f}{\partial x} = 0$$

$$\frac{\partial f}{\partial y} = 0$$

Write down this system.

4.3 How can we find the solution?

© Bernardo Galvão-Sousa, 2026

Newton's Method.
This is a method to approximate the solution of the equation

$$f(x) = 0.$$

This is an iterative method, so we start with an initial approximation x_0.
For each successive approximation, take the linear approximation of f at x_i and take x_{i+1} to be the point where the linear approximation is 0.

4.

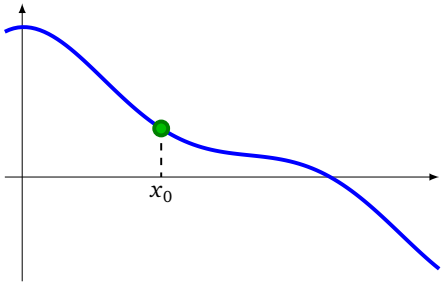

4 From the description above, sketch the point x_1 on the graph on the right when using Newton's method.

4.5 What is the formula for x_1?

4.6 On the graph on the right, sketch the points x_2 and x_3.

4.7 Leveraging python.

(a) Clone the file `chairs_newton.ipynb` into your Jupyter Notebook

(b) In the file, introduce the partial derivative functions and an initial guess.

(c) Run the script

© Bernardo Galvão-Sousa, 2026

Exercise 4

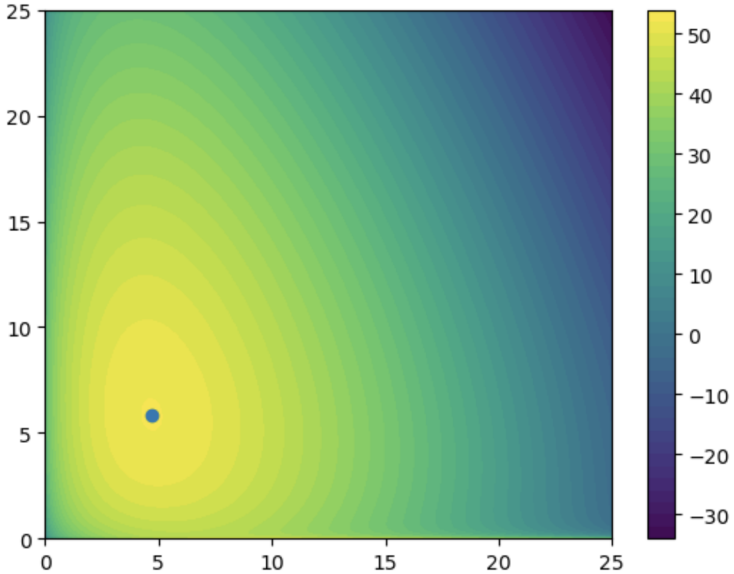

```
Minimum for  4.689577973016851  wooden chairs and  5.852031046491972  aluminum chairs
Profit =  52.072691798595706
```

© Bernardo Galvão-Sousa, 2026

4.6 Leveraging python's minimization tools.

(a) Clone the file `chairs_fmin.ipynb` into your Jupyter Notebook

(b) In the file, introduce the profit function and an initial guess.

(c) Run the script

© *Bernardo Galvão-Sousa, 2026*

Exercise 5

A manufacturer of lawn furniture makes two types of chairs, one with a wood frame and the other with an aluminum frame. The wood frame chair costs \$18 per unit to manufacture and aluminum frame chair costs \$10 per unit to manufacture. The company operates in a market where the number of units that can be sold depends on price. It is estimated that in order to sell x units per day of the wood chair and y units per day of the aluminum chair, the selling price cannot exceed $10 + 31x^{-0.5} + 1.3y^{-0.2}$ dollars per unit for the wood chair and $5 + 15y^{-0.4} + 0.8x^{-0.08}$ dollars per unit for the aluminum chair.

Sensitivity. To compute $p^\star$, you can use `chairs_sensitivity.ipynb`.

5.1 How sensitive is the profit to the parameter $c = 10$ (the production cost of the aluminum chair)

$$S(p^\star, c) \approx \frac{p^\star(c+h) - p^\star(c)}{h} \cdot \frac{c}{p^\star(c)}?$$

5.2 How sensitive is the profit to the parameter $b = 0.4$ (the exponent of y in the selling price of the aluminum chair)

$$S(p^\star, b) \approx \frac{p^\star(b+h) - p^\star(b)}{h} \cdot \frac{b}{p^\star(b)}?$$

© Bernardo Galvão-Sousa, 2026

Constrained Optimization. How do we solve optimization problems with constraints?

Lagrange Multipliers.

We want to minimize (or maximize) a function $f(x)$ with several constraints:

$$g_1(x) = c_1$$
$$\vdots$$
$$g_k(x) = c_k$$

If $x^\star \in \mathbb{R}^N$ is a local optimal of $f(x)$ which satisfies the above constraints, and $\nabla g_1(x^\star), \ldots, \nabla g_k(x^\star)$ are linearly independent, **then**

$$\nabla f(x^\star) = \lambda_1 \nabla g_1(x^\star) + \cdots + \lambda_k \nabla g_k(x^\star), \qquad \text{(LM)}$$

for some scalars $\lambda_1, \ldots, \lambda_k$.

Notes:.

1. This is a necessary, but not sufficient condition.
2. To solve the optimization problem, find candidates x that satisfy it, and then pick the best one.
   - Points for which $\nabla g_1(x), \ldots, \nabla g_k(x)$ are linearly dependent should also be candidates.
3. (LM) $\iff \nabla f(x^\star) \in \operatorname{span}\left\{\nabla g_1(x), \ldots, \nabla g_k(x)\right\}$.
4. The "optimal" values for $\lambda_1, \ldots, \lambda_k$ give important insights on the problem, as we will see – don't ignore them!

© Bernardo Galvão-Sousa, 2026

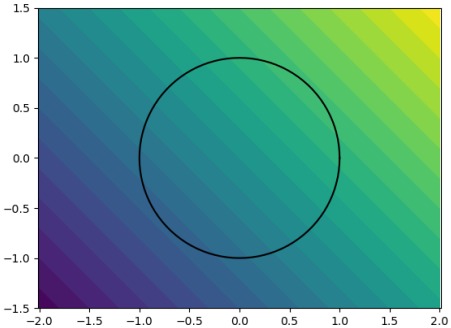

Example. Consider the problem:

- Maximize $x + y$ such that $x^2 + y^2 = 1$.

6.1 Use Lagrange Multipliers to find the maximum (and the minimum).

6.2 If the constraint was $x^2 + y^2 = c$, then what is:

(a) the maximizer point $(x^\star, y^\star)$?

(b) the Lagrange multiplier $\lambda^\star$?

(c) the maximum $f(x^\star, y^\star)$?

6.3 Compare $\lambda^\star$ with $\dfrac{\partial f(x^\star, y^\star)}{\partial c}$.

6.4 Based on this relation, give an interpretation for the Lagrange Multiplier.

© Bernardo Galvão-Sousa, 2026

Define the problem.

> The production side of the electrical power grid[a] consists of hundreds or thousands of power plants that vary in fuel sources (coal, nuclear, hydroelectric, solar, wind, stored energy in the batteries of electric vehicles, etc.) and characteristics (age, efficiency, automated, etc.).
> How can the power consumption load be allocated to these plants to minimize cost?
>
> [a] This example is based on Huijuan Li in 'Lagrange Multipliers and their Applications'.

Make Assumptions.

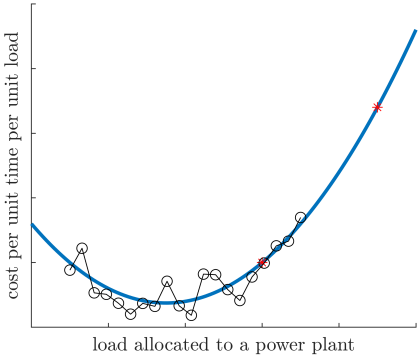

- Each power plant is summarized by a cost curve which tells how much a given load costs. Generally, the cost per unit time per unit load of operating a power plant is a concave function of load as in the figure below: small and large loads are expensive.
- For simplicity, we will approximate these quadratics by a linear function with one parameter: the cost per unit time per unit load is $c(x) = ax + 1$, so the cost rate function has the form $f(x) = (ax + 1)x = ax^2 + x$.

- N = number of power plants
- x_i = load assigned to power plant i (in MW)
- X = total load (in MW)(In Toronto the average total load is 2500 MW.).
- C = cost rate of power generation (in \$/h)
- $f_i(x_i)$ = cost rate function for power plant i (in \$/h)

© Bernardo Galvão-Sousa, 2026

Build a model.

7.1 Find an equation relating X and x_i.

7.2 Find a formula for C.

7.3 Formulate the problem we want to solve.

Assess the model.

We are going to assume the following:

- Three power plants identified with the parameters:
  - $a_1 = 0.0625$
  - $a_2 = 0.0125$
  - $a_3 = 0.0250$
- The total load is 925 MW

7.4 Solve the problem.

Report the results.

7.5 What is the interpretation of $\lambda^\star$ the "optimal" Lagrange multiplier?

7.6 What is the sensitivity of the cost with respect to the parameters a_i and X? What does that mean about the model?

© *Bernardo Galvão-Sousa, 2026*

Robustness.

8.

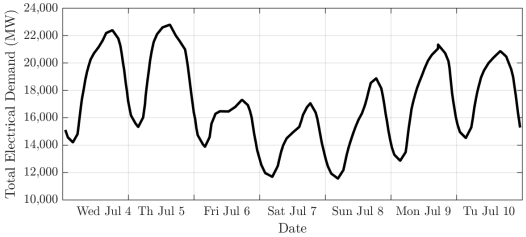

1 The parameter X varies significantly (regularly by over 50% in a day), so understanding it is very important.

It is crucial to understand how the optimal cost and loads change with X.

8.2 Is the quadratic model for f_i good? You can try different functions.

8.3 Should there be other constraints on x_i? We only imposed $x_i > 0$, but we probably should impose upper bounds too.

8.4 What about transportation costs? There can be losses of up to 20% on high-tension transmission lines.

8.5 We have a static model, where the power plants operate always at the same load. We might want to consider a dynamic optimization model.

© Bernardo Galvão-Sousa, 2026

Linear Programming[a]. A family farm has 1250 hectares[b] of land for planting. Possible crops that they could plant are corn, wheat, and oats. There are 400 hectare-m (a volume) of water available for irrigation and 600 hours of labour per week available. The requirements and expected yields are shown below.

	corn	wheat	oats
irrigation (ha-m / ha)	1.0	0.3	0.5
labour (person-h / week / ha)	1.6	0.4	0.6
yield ($/ha)	1400	420	700

We want to maximize the total yield.

[a] based on a problem from Meerschaert's 'Mathematical Modeling'.
[b] 1 hectare = 1 ha = 10 000 m^2.

Introduce the following variables:

- x_i = hectares planted of $i = 1$ corn, $i = 2$ wheat, $i = 3$ oats
- w = the total irrigation used in ha-m
- ℓ = the total labour used in person-h / week
- a = the total area planted in hectares
- y = the total yield in $

9.1 Find expressions for w, ℓ, a, y

9.2 What are the constraints on the variables defined?

9.3 Formulate the optimization problem we want to solve in standard linear programming form:

$$\begin{aligned} &\text{Objective:} && \max\ \vec{c}^T\vec{x} \\ &\text{Constraints:} && A\vec{x} \leq \vec{b} \\ & && \vec{x} \geq \vec{0} \end{aligned}$$

9.4 Use `farm-linearprog.ipynb` to find the solution.

© Bernardo Galvão-Sousa, 2026

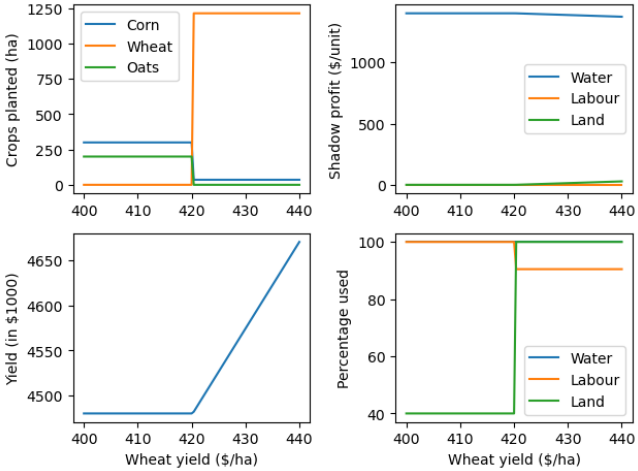

We ran the same model with the Wheat Yield ranging from \$400/ha to \$440/ha and obtained the following graphs.

9.5 Interpret the results and the shadow profit (— shadow cost).

© Bernardo Galvão-Sousa, 2026

Modified farming problem. We modify the original optimal farming problem to include the notion of plots. The 1250 hectares farm is broken down into 5 plots of 240 hectares each and one 50 hectare plot. For convenience, the farmers want to plot only one crop on each plot. As before, 400 ha-m of water and 600 hours of labour are available. The requirements and expected yields are shown below.

	corn	wheat	oats
irrigation (ha-m / ha)	1.0	0.3	0.5
labour (person-h / week / ha)	1.6	0.4	0.6
yield ($/ha)	1400	420	700

We want to maximize the total yield.

Introduce the variables:

- x_1, x_2, x_3 are the number of large plots of corn, wheat, and oats respectively;
- x_4, x_5, x_6 are the number of small plots of corn, wheat, and oats respectively.

10.1 Set up and solve the problem.

10.2 Interpret the results.

© Bernardo Galvão-Sousa, 2026

Ice Cream[a].

Suppose a manufacturing company receives an order for B units to be delivered at time T, e.g. Sobeys has placed an order for $B = 100$ pallets of Chapman's vanilla ice-cream for a promotion starting in $T = 10$ days.

Chapman's Ice Cream must decide when to produce their tasty product. They don't want to produce it early since they will have to pay to keep it frozen until the order is due. They also do not want to produce it the day before it is due since running the production line fast might have a large cost.

[a] Based on an example from Kamien and Schwartz's 'Dynamic Optimization'

Let $x(t)$ be the inventory at time t and suppose that $x(0) = 0$ and to fill the order we need $x(T) = B$ (boundary conditions).

11.1 Let us divide the time interval $[0, T]$ into N "chunks". What is the length Δt of each?

11.2 Let Δx_n be the number of units produced during the nth time interval. Find a formula relating Δx_n with $x(t)$. Find an equation relating Δx_n with B.

11.3 We need to consider the cost of storing the produced units in inventory: assume that each unit has a cost of c_2 per unit time. What is the total inventory cost?

11.4 We want to model the fact that running machines faster is more costly. What is a model for the cost of producing Δx_n units during a time interval of length Δt that quantifies this?

11.5 What is the total production cost?

11.6 What is the total cost?

11.7 What are the constraints for the variables?

11.8 Approximate the solution.

© Bernardo Galvão-Sousa, 2026

Exercise 12

In the previous problem, instead of modelling it using **discrete time**, we can model it using **continuous time**.

Then, we have the following:

- $\frac{dx}{dt}(t) =$ units produced per unit time (at time t)
- Inventory cost $= \displaystyle\int_0^T c_2 \frac{dx}{dt}(t)(T-t)\,dt = \int_0^T c_2 x(t) dt$ (why?)
- Production cost $= \displaystyle\int_0^T c_1 \left(\frac{dx}{dt}\right)^2 dt$ (why?)

We can formulate the problem as

Objective: $\displaystyle\min \int_0^T c_1(x'(t))^2 + c_2 x(t)\,dt$

Constraints: $x(0) = 0$ and $x(T) = B$
$x'(t) \geq 0$

The goal here is to find a function $x(t)$. This is a problem in **Calculus of Variations**.

© Bernardo Galvão-Sousa, 2026

Euler-Lagrange Equation.
We want to find a function $x : [t_0, t_1] \to \mathbb{R}$ that minimizes the functional:

$$\min \int_{t_0}^{t_1} F(t, x(t), x'(t))\, dt$$

and $x(t_0) = x_0$ and $x(t_1) = x_1$.

When we want to find a minimizer of a function, *we set the derivative to zero.*

13.1 The definition of derivative for a real function is

$$f'(x) = \lim_{\varepsilon \to 0} \frac{f(x+\varepsilon) - f(x)}{\varepsilon}$$

We only have one direction for ε, so this limit suffices. For a function of multiple variables, we introduced the notion of partial derivative:

$$\frac{\partial f}{\partial x_i}(\vec{x}) = \lim_{\varepsilon \to 0} \frac{f(\vec{x} + \varepsilon \vec{e}_i) - f(\vec{x})}{\varepsilon}$$

Our case is similar, but instead of having vectors as inputs, our inputs are functions $x(t)$, so our definition must be adapted to:

- Let $y(t) = x(t) + \varepsilon v(t)$

What are conditions on $v(t)$ that guarantee that $y(t)$ is an admissible function for the problem formulated in the blue box above?

13.2 Let $g(\varepsilon) = \int_{t_0}^{t_1} F(t, y(t), y'(t))\, dt$. Expand the formula for $g(\varepsilon)$.

13.3 Expand $g'(0)$.

13.4 Set $g'(0) = 0$ and solve.

Hint: If $\int_a^b f(t)v(t)\, dt = 0$ for every function $v(t)$ satisfying $v(a) = v(b) = 0$, then $f(t) = 0$ for all $t \in (a, b)$.

© Bernardo Galvão-Sousa, 2026

Euler-Lagrange Equation.
The minimizer $x^\star(t)$ of the functional

$$\min \int_{t_0}^{t_1} F(t, x(t), x'(t))\, dt$$

with $x(t_0) = x_0$ and $x(t_1) = x_1$ satisfies the **Euler-Lagrange Equation**:

$$\frac{\partial F}{\partial x}(t, x^\star, x^{\star\prime}) = \frac{d}{dt}\frac{\partial F}{\partial x'}(t, x^\star, x^{\star\prime}).$$

We will look back to **Exercise 12**.

14.1 Use the Euler-Lagrange Equation to obtain a Differential equation for $x(t)$.

14.2 Solve the differential equation with the boundary conditions.

14.3 We required $x'(t) \geq 0$. Does this solution satisfy this condition?

14.4 To get a solution that satisfies $x' \geq 0$, we need to consider a solution that doesn't produce any units for a while:

$$x(t) = \begin{cases} 0 & \text{if } t < t_1 \\ z(t) & \text{if } t_1 \leq t \leq T \end{cases}$$

What is t_1 and what is the function $z(t)$?

14.5 If we add a constraint $x'(t) \leq M$, how would that modify the solution? What does this restriction mean in the ice-cream context?

© Bernardo Galvão-Sousa, 2026

Dynamical Models

© Bernardo Galvão-Sousa, 2026

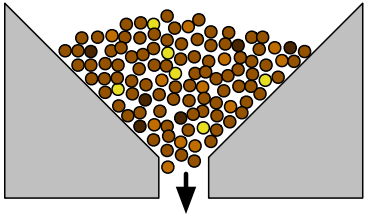

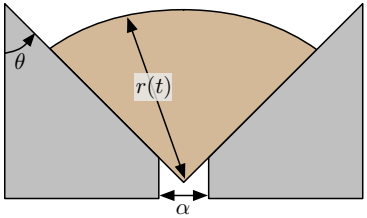

The following ordinary differential equation models a crowd leaving a stadium through an exit

$$2\theta r \frac{dr}{dt} = -k\alpha\sqrt{r}$$

based on the premise

(TL) Torricelli's Law: The area of the region occupied by the crowd decreases proportionally to the width of the exit times the square root of its radius.

16.1 How is the premise expressed in the differential equation?

16.2 Sketch a slope field for this model

`https://www.desmos.com/calculator/lxb4g6cuiz`

and use it to study how the time it would take to evacuate that section depends on the parameters.

16.3 Using Euler's method, estimate how long it would take to evacuate a stadium with $\alpha = k = 1$, $\theta = \frac{\pi}{5}$ and $r(0) = 2$.

© Bernardo Galvão-Sousa, 2026

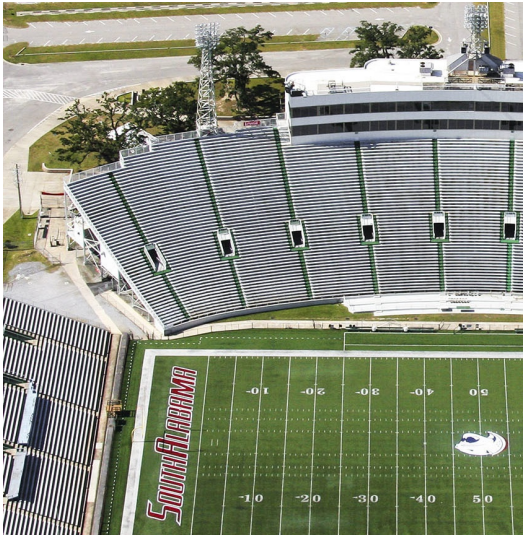

Ladd Peebles Stadium

According to the paper ‘‘`A study of stadium exit design on evacuation performance`’’ studying the Ladd Peebles stadium:

- The average person occupies 0.15m^2.
- The stadium fits 1200 people in one section.
- The exits are 1.5m wide.

17.1 According to an experiment in the paper, it took 8 minutes to evacuate the stadium. Use this to estimate k for Ladd Peebles.

17.2 In the same paper, “for safety, the maximum flow through an exit is 109 people per meter-width per minute.” Does Ladd Peebles satisfy this safety concern?

© *Bernardo Galvão-Sousa, 2026*

Numerical Methods for:

$$y' = f(t, y)$$

Euler Method.

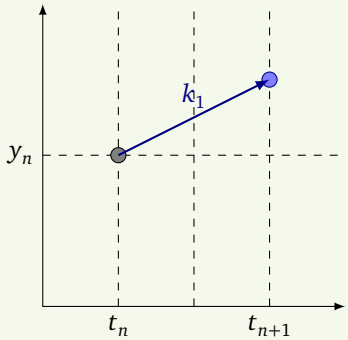

$$y_{n+1} = y_n + hk_1$$
$$k_1 = f(t_n, y_n)$$

Heun Method (Improved Euler).

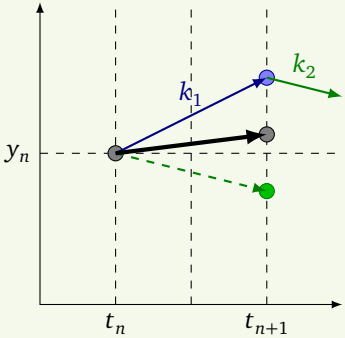

$$y_{n+1} = y_n + h\frac{k_1 + k_2}{2}$$
$$k_1 = f(t_n, y_n)$$
$$k_2 = f(t_n + h, y_n + hk_1)$$

© Bernardo Galvão-Sousa, 2026

Runge-Kutta Method (4th order).

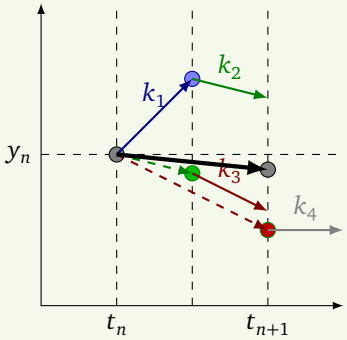

$$
\begin{aligned}
y_{n+1} &= y_n + h\frac{k_1 + 2k_2 + 2k_3 + k_4}{6} \\
k_1 &= f(t_n, y_n) \\
k_2 &= f(t_n + \frac{h}{2}, y_n + \frac{h}{2}k_1) \\
k_3 &= f(t_n + \frac{h}{2}, y_n + \frac{h}{2}k_2) \\
k_4 &= f(t_n + h, y_n + hk_3)
\end{aligned}
$$

Desmos with all these three methods: `https://www.desmos.com/calculator/haolaltd9s`

Consider the ODE $\dfrac{dy}{dx} = 2x\sin(x^2)$.

18.1 Recall the meaning of the line segments in the slope field for this ODE.

18.2 Consider the solution satisfying $y(0) = 0$. With a step $h = 0.1$, find the largest interval that the approximations stay within 0.1 distance of the exact solution.

© Bernardo Galvão-Sousa, 2026

Dimensional Analysis

Seven Fundamental Dimensions.

There are seven fundamental dimensions:

Dimension	Symbol	SI Unit	
length	L	metre	m
mass	M	kilogram	kg
time	T	second	s
electric current	I	ampere	A
temperature	Θ	kelvin	K
amount	N	mole	mol
light intensity	J	candela	cd

Note: Sometimes, we use charge Q (SI Unit coulomb C) as a fundamental dimension instead of current.

19.1 When can we add/subtract quantities? With different dimensions? With the same dimensions?

19.2 When can we equate quantities? With different dimensions? With the same dimensions?

19.3 When can we multiply/divide quantities? With different dimensions? With the same dimensions?

19.4 It is convenient to define some functions as a power series (e.g. $e^x = 1 + x + \frac{x^2}{2} + \frac{x^3}{6} + \cdots$). What condition on the dimension of x is required to be able to do this?

19.5 What are the dimensions of a derivative $\frac{dy}{dx}$? What are the dimensions of an integral $\int y\,dx$?

Modelling: Relationship between the variables in a model must be dimensionally consistent.

© Bernardo Galvão-Sousa, 2026

Exercise 20

Non-Dimensionalization. Consider the model for a mass undergoing radioactive decay:

$$\frac{dm}{dt} = -km$$

with $m(0) = m_0$.

20.1 What are the units of k? What are the units of $t_c = \frac{1}{k}$?

20.2 Introduce new variables: $\tau = \frac{t}{t_c}$ and $\overline{m}(\tau) = \frac{m(t)}{m_0}$. What is the ODE satisfied by $\overline{m}(\tau)$? What are its units? What are the parameters for this equation?

© Bernardo Galvão-Sousa, 2026

Spruce Budworm Outbreak. Consider the model for spruce budworm outbreak in Eastern Canada.[a]

$$\frac{dN}{dt} = RN\left(1 - \frac{N}{K}\right) - \frac{BN^2}{A^2 + N^2}.$$

The first term accounts for resource-limited population growth within a tree and the second term accounts for the predation of the budworms by birds.

[a] See "Nonlinear Dynamics and Chaos" by Strogatz.

21.1 What are the units of N, A, B, K?

21.2 To "non-dimensionalize" this ODE, what variable would you consider instead of N? What ODE is satisfied by your new variable? How many parameters do you have now?

© Bernardo Galvão-Sousa, 2026

Dimensional Matrix. The dimensional matrix $\mathcal{D}$ is a matrix where its (i, j) entry gives the power of the ith dimension of the jth variable.

Buckingham Pi Theorem. Any physical relation involving N dimensional variables can be written in terms of a complete set of $N - r$ independent dimensionless variables, where r is the rank of the dimensional matrix $\mathcal{D}$.
The notational convention for the Buckingham Pi Theorem is that the "pi's", $\Pi_1, \ldots, \Pi_{N-r}$ represent dimensionless variables and a relation between them is given by $F(\Pi_1, \ldots, \Pi_{N-r}) = 0$.

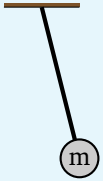

Consider a pendulum. We make assumptions:

- The pivot is frictionless
- The rod is massless
- Air resistance is neglected
- The ceiling is infinitely rigid
- ...

22.1 What are the units of the following variables of interest?

(a) Period of the swing $[P] =$

(b) Pendulum mass $[m] =$

(c) Pendulum rod length $[\ell] =$

(d) Gravitational acceleration $[g] =$

(e) Amplitude of the swing $[\Theta] =$

© Bernardo Galvão-Sousa, 2026

22.2 Let us create the dimensional matrix:

- One column for each variable of interest (remember the order used for later)
- One row for each dimension
- Each term contains the power of the corresponding dimension for the corresponding variable

$$\begin{array}{cc} & \begin{array}{ccccc} [P] & [m] & [\ell] & [g] & [\Theta] \\ \downarrow & \downarrow & \downarrow & \downarrow & \downarrow \end{array} \\ \mathcal{D} = & \begin{bmatrix} & & & & \\ & & & & \\ & & & & \end{bmatrix} \end{array} \begin{array}{l} \\ \leftarrow M \\ \leftarrow L \\ \leftarrow T \end{array}$$

22.3 What is the rank of this matrix?

22.4 What is the dimension of the null space?

22.5 Find a basis for the null space.

© Bernardo Galvão-Sousa, 2026

For each vector of the null space basis,

$$\begin{bmatrix} 2 \\ 0 \\ -1 \\ 1 \\ 0 \end{bmatrix}, \begin{bmatrix} 0 \\ 0 \\ 0 \\ 0 \\ 1 \end{bmatrix}$$

Buckingham Pi Theorem states that these correspond to non-dimensional variables Π_1 and Π_2:

$$\Pi_1 = \frac{P^2 g}{\ell} \quad \text{and} \quad \Pi_2 = \Theta$$

and that there is a relation between them:

$$F(\Pi_1, \Pi_2) = 0 \quad \text{or} \quad \Pi_1 = f(\Pi_2) \quad \Leftrightarrow \quad \frac{P^2 g}{\ell} = f(\Theta)$$

which implies that

$$P = \sqrt{\frac{\ell}{g}} \cdot \overline{f}(\Theta),$$

or in other words, the fact that the *period of the pendulum is proportional to the square root of its length* is a consequence of a pure dimensional analysis of the variables in the problem.

22.6 Recall the ODE for the pendulum: $\frac{d^2\theta}{dt^2} = -\frac{g}{\ell}\sin(\theta)$. Linearize[a] it near the equilibrium $\theta = 0$.

22.7 Solve the linearized pendulum ODE, and compare the period of the linearized model to the nonlinear one.

[a] If you are not comfortable with linearization of an ODE, check exercise 61 on `https://raw.githubusercontent.com/siefkenj/IBLODEs/main/dist/odes.pdf`.

© Bernardo Galvão-Sousa, 2026

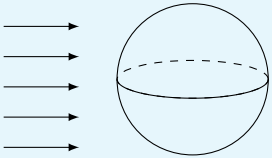

Consider the flow past a sphere.

You don't need to know much about fluid dynamics to be able to deduce some properties of the flow.

The sphere is in a fluid (water) and we measure the force necessary to keep the sphere from moving downstream.
We want to understand how the drag force depends on the upstream velocity.

23.1 What are the units of the variables of interest[a]?

(a) drag force $[F] =$

(b) upstream velocity $[v] =$

(c) fluid density $[\rho] =$

(d) sphere diameter $[D] =$

(e) fluid viscosity[b] $[\mu] =$

23.2 Create a dimension matrix $\mathcal{D}$.

23.3 What is its rank? What is the dimension of its null space? Find a basis for its null space.

23.4 What are the non-dimensional variables Π's from Buckingham Pi Theorem?

23.5 What relations do you obtain?

[a] This choice is part of the modelling process.

[b] Fluid viscosity is the sphere's resistance to deformation by shear stress. To help with the units, the formula for the Force from viscosity is $F = \mu \cdot A \cdot u/y$, where A is area, u is velocity and y is position.

© Bernardo Galvão-Sousa, 2026

Exercise 24

24.1 Use Buckingham Pi Theorem on Exercise 20 about radioactive decay.

24.2 Use Buckingham Pi Theorem on Exercise 21 about the budworm population.

© *Bernardo Galvão-Sousa, 2026*

Dog Shampoo. Scientists are testing the effect of different dog shampoos. Let

- F = number of fleas (in millions)
- D = number of dogs (in thousands)
- a = effect of different dog shampoos

and consider the model:

$$F' = -(1+a)F + D - 2$$
$$D' = -2F + (1-a)D + 1$$

which is based on the following premises:

($P1_F$) Ignoring all else, the number of parasites decays in proportion to its population (with constant $1+a$).

($P2_F$) Ignoring all else, parasite numbers grow in proportion to the number of hosts (with constant 1).

($P1_D$) Ignoring all else, hosts numbers grow in proportion to their current number (with constant $1-a$).

($P2_D$) Ignoring all else, host numbers decrease in proportion to the number of parasites (with constant 2).

($P1_C$) Anti-flea collars remove 2 million fleas per year.

($P2_C$) Constant dog breeding adds 1 thousand dogs per year.

25.1 How are the premises expressed in the differential equations?

25.2 Find the equilibrium solutions for each value of $-1 \leq a \leq 1$.

25.3 Use `fleas_dogs.ipynb` and eigenvalues to check the stability[a] of the equilibrium points for different values of $-1 \leq a \leq 1$.

[a] If you are not comfortable with studying the stability of the equilibrium solutions of a system of ODEs, then check exercises 32–61 of the `MAT244 in-class exercises`. You can also check sections 2.4 and 2.5 of the textbook `‘Diffy Qs’ by Jiri Lebl`.

© Bernardo Galvão-Sousa, 2026

Mammalian Circadian Clock.

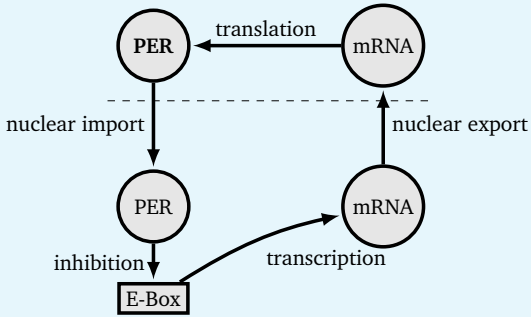

When the enhancer-box (E-Box) on the DNA is active, messenger RNA (mRNA) is produced. The mRNA is exported from the nucleus where it is translated into PER protein. The protein is imported into the nucleus where it inhibits the E-Box. It is the cytosolic concentration of PER (highlighted) that indicates the time of day.

We get the model:

- x_1 = enhancer box on the DNA (E-box)
- x_2, x_3 = mRNA inside/outside the nucleus
- x_4, x_5 = PER outside/inside the nucleus

We get:

$$x_1' = -x_1 + e^{-\alpha x_5} \qquad x_4' = -x_4 + x_3$$
$$x_2' = -x_2 + x_1 \qquad x_5' = -x_5 + x_4$$
$$x_3' = -x_3 + x_2$$

where the exponential term represents the fact that the PER protein inhibits the E-box with "strength" α.

26.1 Find an approximation for the equilibrium solution for $\alpha = 1$.

26.2 This is a nonlinear problem. To linearize[a] it around an equilibrium solution, find the Jacobian (or total derivative) J.

26.3 Use `circadian.ipynb` and eigenvalues to check the stability of the equilibrium points for different values of $\alpha \in [0, 100]$.

[a] If you are not comfortable with linearization of a system of ODEs, check exercise 61 on `https://raw.githubusercontent.com/siefkenj/IBLODEs/main/dist/odes.pdf`.

© Bernardo Galvão-Sousa, 2026

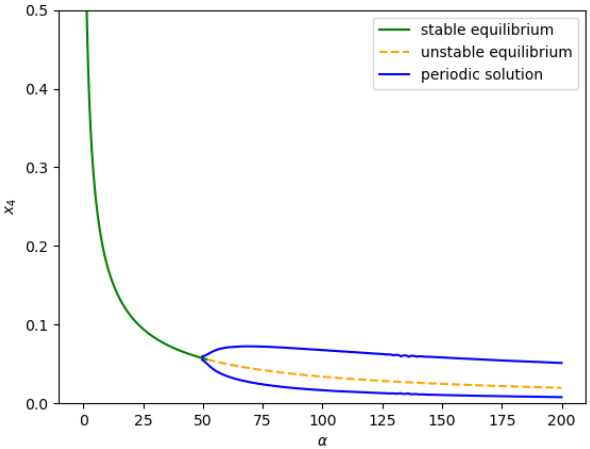

From the previous question, we obtained equilibrium solutions that changed from stable to unstable as we changed the parameter α – see the graph below.

This is called a **bifurcation**.

Another type of bifurcation involves the creation of disappearance of equilibria as a parameter changes.

There are several typical types of bifurcations.

© *Bernardo Galvão-Sousa, 2026*

Bifurcations.

A (local) **bifurcation** occurs when a parameter change causes the stability of an equilibrium to change.
We will study four typical types of bifurcations.

1. **Saddle-node bifurcation**. Two equilibria collide and annihilate each other.
2. **Transcritical bifurcation**. An equilibrium exists for all values of a parameter and is never destroyed. However, the equilibrium interchanges its stability with another equilibrium as the parameter changes.
3. **Pitchfork bifurcation**. One equilibrium transitions to three equilibria as a parameter changes.
4. **Hopf bifurcation**. A periodic orbit appears (or disappears) through a change in the stability of an equilibrium point – this means that we transition from purely imaginary to complex eigenvalues.

Decide on the type of bifurcation for each ODE.

27.1 The ODE from Exercise 25.

27.2 The system of ODEs from Exercise 26.

27.3 The ODE $\frac{dx}{dt} = rx - x^2$.

27.4 The ODE $\frac{dx}{dt} = r + x^2$.

27.5 The ODE $\frac{dx}{dt} = rx - x^3$.

27.6 The following system of ODEs as μ changes:

$$\begin{cases} \frac{dx}{dt} &= \mu x - \omega y \\ \frac{dy}{dt} &= \omega x + \mu y \end{cases}$$

27.7 The Lotka-Volterra model for $0 < a < 1$:

$$\begin{cases} \frac{dx}{dt} &= axy - x - 2 + \frac{1}{a} \\ \frac{dy}{dt} &= y - \frac{1}{2}xy - 2 + \frac{1}{a} \end{cases}$$

© Bernardo Galvão-Sousa, 2026

Transport Equation.

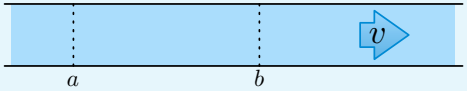

Consider a river with the water moving at speed v.

We want to model $w(x,t)$, the density of pollutant in the river at the point x and time t.

28.1 How much pollutant is there in $[a,b]$?

28.2 How does pollutant change in $[a,b]$?

28.3 Find a "conservation of pollutant" equation.

28.4 Simplify the equation to obtain a PDE for $w(x,t)$.

Hint: Recall the FTC: $f(b)-f(a)=\int_a^b f'(x)dx$.

© Bernardo Galvão-Sousa, 2026

Method of Characteristics.

This is a method to solve a specific type of Partial Differential Equations:

$$u_t(x,t) + f(x,t) \cdot u_x(x,t) = g(x,t).$$

The idea is to interpret the left-hand side as a total derivative with respect to t:

$$\frac{du}{dt}(x(t),t) = u_t(x,t) + f(x,t)u_x(x,t),$$

which implies that

$$\begin{cases} \frac{dx}{dt} = f(x,t) & \text{(moving observer)} \\ \frac{d}{dt}[u(x(t),t)] = g(x(t),t) & \text{(solution for the observer)} \end{cases}$$

The moving observers $x(t)$ are called the *characteristics*. This method allows us to "transform" a PDE into two ODEs.

Video: `https://youtu.be/tNP286WZw3o`

29.1 Find the solution of the transport equation from Exercise 28 using the Method of Characteristics with the initial condition $u(x,0) = p(x)$.

29.2 Find the solution of the same problem with an accelerating river: $v = 3t^2$.

29.3 Find the solution for $w_t + 5w_x = 2$.

29.4 Find the solution for $w_t + 3t^2 w_x = 2$.

29.

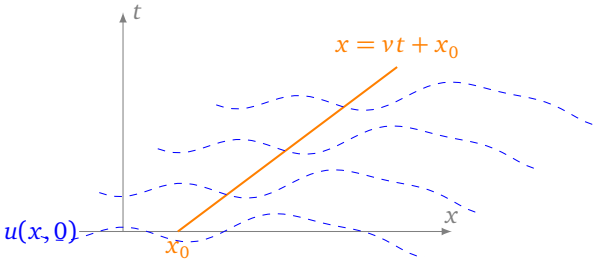

5 Find the solution for $w_t + 3t^2 w_x = -x$.

© Bernardo Galvão-Sousa, 2026

Traffic Flow.

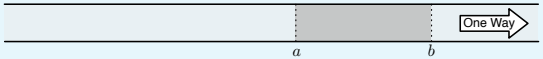

We want to model how traffic flows on a one way road.

Let

- $\rho(x,t) =$ density of cars (number of cars per km)
- $\phi(x,t) =$ number of cars passing the point x per hour

And assume:

(C) Cars are conserved (they are not destroyed nor created on the road)

30.1 What is the total number of cars in the section of the road $x \in [a,b]$ at time t?

30.2 How does the total number of cars change in $[a,b]$?

30.3 Obtain an equation relating $\rho(x,t)$ and $\phi(x,t)$. The equation should not include a or b.

© Bernardo Galvão-Sousa, 2026

We need to model how fast cars move on the road: $\phi(x,t)$.

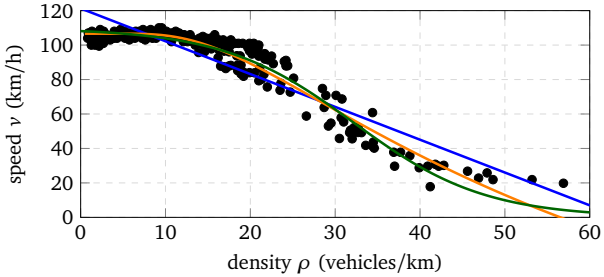

Below we graphed measurements for density and speed at the highway 401[a] together with three different models to fit the data.

It shows three models:

- Greenshields model (linear fit of the data): $v(\rho) = v_{\max}\left(1 - \frac{\rho}{\rho_{\max}}\right)$
- Newel model
- Logistic model: $v(\rho) = v_{\max}/\left(1 + e^{-k(\rho-\rho_0)}\right)$

30.4 Using the Greenshields model, find an expression for $\phi(x,t)$.

30.5 Obtain a PDE for $\rho(x,t)$.

[a] Data from the paper "Calibrating Steady-State Traffic Stream and Car-Following Models Using Loop Detector Data" by H Rakha and M Arafeh

© Bernardo Galvão-Sousa, 2026

Exercise 31

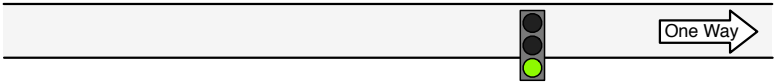

Let us study two interesting cases.

31.

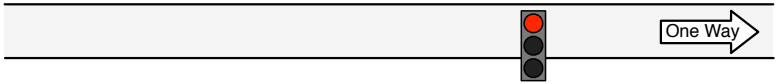

1 What is the initial car density $\rho(x,0) = \rho_0(x)$ on a one way road with a traffic light that just turned from **red** to **green**?

31.2 To model a light turning from **green** to **red**, we need to be more creative. What is an initial car density $\rho(x,0) = \rho_0(x)$ that will guarantee incoming cars have to stop at the red light?

© *Bernardo Galvão-Sousa, 2026*

Traffic flow scenario.

We want to solve the following traffic flow problem:

$$\rho_t + v_{\max}\left(1 - \frac{2\rho}{\rho_{\max}}\right)\rho_x = 0 \quad \text{(Traffic flow model)}$$

$$r(x,0) = f(x) = \begin{cases} \rho_{\min} & \text{for } x < 0 \\ \rho_{\max} & \text{for } x > 0 \end{cases}$$

Consider the following parameters:

- $v_{\max} = 60$
- $\rho_{\max} = 120$
- $\rho_{\min} = 20$

32.1 What are the characteristics $x(t)$ (moving observers) for this problem?

32.2 What is the density $\rho(x,t)$?

32.

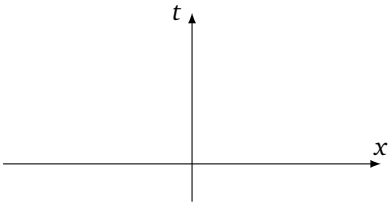

3 Sketch the characteristics and mark the values of ρ on the same graph below.

32.4 What is $\rho(0,2)$?

© Bernardo Galvão-Sousa, 2026

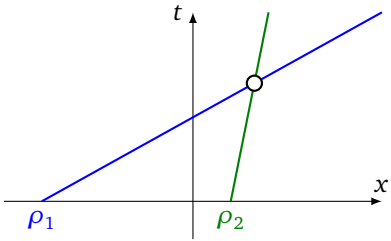

When characteristics intersect, this means that the solution **cannot be continuous**.

So we need to find a **discontinuous** solution.

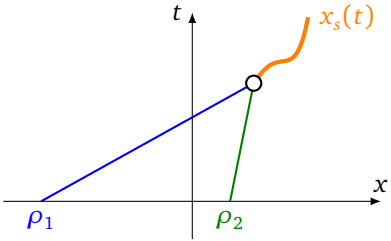

- Assume that the discontinuity forms a curve $x_s(t)$.

33.1 What should the discontinuity $x_s(t)$ be?

© Bernardo Galvão-Sousa, 2026

Exercise 34

We need to step back for a moment and review some Calculus.

Consider a function

$$F(x) = \int_0^z g(x)\,dx$$

and consider a differentiable function $h(t)$.

34.1 What is $F'(z)$?

34.2 What is $F'(g(t))$? What is $[F(h(t))]'$?

34.3 What is $\left[\int_0^{h(t)} g(x)\,dx\right]'$? What is $\left[\int_{h(t)}^1 g(x)\,dx\right]'$?

© Bernardo Galvão-Sousa, 2026

Exercise 35

We need to go back to the derivation of the traffic flow model.

We had the following:

$$\frac{d}{dt}\left[\int_a^b \rho(x,t)\,dx\right] = \phi(a,t) - \phi(b,t)$$

We then took the derivative inside the integral, because we assumed that the density ρ was differentiable (thus continuous). Now we know it is not, so we must break up the interval of integration into "chunks" where ρ is continuous.

We now assume that $\rho(x,t)$ is discontinuous across $x = x_s(t)$.

35.1 Expand the left-hand side of the equation into integrals with continuous integrands.

35.2 We know that $\phi = \phi(\rho)$. Take the limits

$$a \to (x_s(t))^- \quad \text{and} \quad b \to (x_s(t))^+$$

and obtain an ODE for $x_s(t)$.

This ODE is called the **Rankine-Hugoniot shockwave condition**.

© Bernardo Galvão-Sousa, 2026

36.1 Use the Rankine-Hugoniot shockwave condition to find the full solution of Exercise 32.

36.2 Compare the solution to the numerical solution using the Lax-Friedrichs method in `traffic_flow_LaxFriedrichs.ipynb`.

Note that to use this method, we wrote the PDE as $\rho_t + (\phi(\rho))_x = 0$ with $\phi(\rho) = v_{\max}\left(1 - \frac{\rho}{\rho_{\max}}\right)\rho$.

Note also that the method is very sensitive to the choice of Δx and Δt: it only works when $\frac{\Delta t}{\Delta x}$ is small enough.

36.

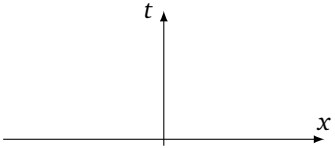

3 Trace the paths of the cars starting at $x_0 = -10, -5, 0, 2.5$.

36.4 What happens when cars slow down gradually? Find the solution for the initial condition

$$r(x,0) = f(x) = \begin{cases} \rho_{\min} & \text{for } x < -1 \\ \rho_{\max} + (\rho_{\min} - \rho_{\max})x & \text{for } -1 \le x \le 0 \\ \rho_{\max} & \text{for } x > 0 \end{cases}$$

36.5 How would the model change if there is an on-ramp at $x = 0$?

© Bernardo Galvão-Sousa, 2026

Probability Models

© Bernardo Galvão-Sousa, 2026

Introduction to continuous probability.

- Continuous random variables take values according to a **probability density function (pdf)**

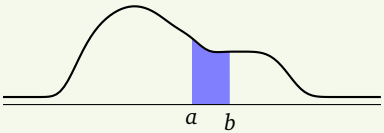

- We evaluate the probability that a random variable has a value in an interval by integrating the pdf over that interval:

$$\Pr(a \leq T \leq b) = \int_a^b f_T(t)\, dt,$$

where $f_T(t)$ is the pdf.

- Since T must have a value, we have

$$\int_{-\infty}^{\infty} f_T(t)\, dt = 1.$$

- It is convenient to define the **cumulative distribution function (cdf)** $F_T(t)$ and the complementary cumulative distribution function (ccdf) $\tilde{F}_T(t)$ as

$$F_T(t) = \Pr(T \leq t) = \int_{-\infty}^{t} f_T(\tau)\, d\tau$$

$$\tilde{F}_T(t) = \Pr(T \geq t) = \int_{t}^{+\infty} f_T(\tau)\, d\tau$$

- These functions are related by $F_T(t) = 1 - \tilde{F}_T(t)$.
- By the FTC, we also have $\frac{dF_T}{dt}(t) = f_T(t)$.
- The **mean** of the random variable T is

$$\mu_T = \int_{-\infty}^{\infty} t \cdot f_T(t)\, dt.$$

Conditional Probability. $\Pr(A|B) =$ Probability that A will happen given that B has happened $= \dfrac{\Pr(A \text{ and } B)}{\Pr(B)}$.

© Bernardo Galvão-Sousa, 2026

Hazard function.

We also define the *hazard function* $h_T(t)$, which is the probability density function of an event that has not happened yet will occur imminently.

We then have

$$\begin{aligned}
h_T(t) &= \lim_{\Delta t \to 0^+} \frac{\Pr(t \le T \le t + \Delta t | T \ge t)}{\Delta t} \\
&= \lim_{\Delta t \to 0^+} \frac{\Pr(t \le T \le t + \Delta t \text{ and } T \ge t)}{\Pr(T \ge t)\Delta t} \\
&= \lim_{\Delta t \to 0^+} \frac{\Pr(T \le t + \Delta t) - \Pr(T \le t)}{\Pr(T \ge t)\Delta t} \\
&= \underbrace{\lim_{\Delta t \to 0^+} \frac{F_T(t + \Delta t) - F_T(t)}{\Delta t}}_{= \frac{dF_T}{dt}} \cdot \frac{1}{\tilde{F}(t)} \\
&= \frac{f_T(t)}{\tilde{F}(t)}
\end{aligned}$$

38.1 Show that $\frac{d\tilde{F}_T}{dt} = -f_T$.

38.2 Find an ODE that relates $\tilde{F}_T$ and $h(t)$ and use it to show that

$$\tilde{F}_T(t) = e^{-\int_{-\infty}^{t} h_T(\tau)\, d\tau}$$

38.3 Show that the mean satisfies

$$\mu_T = \int_{-\infty}^{\infty} \tilde{F}_T(t)\, dt.$$

© Bernardo Galvão-Sousa, 2026

Exponential Random Variable.
The exponential random variable $T \sim \text{Exp}(\gamma)$ is defined by the pdf:

$$f_T(t) = \begin{cases} \gamma e^{-\gamma t} & \text{if } t \geq 0 \\ 0 & \text{otherwise} \end{cases}$$

Let us study the **exponential random variable**:

$$T \sim \text{Exp}(\gamma).$$

39.1 Find an expression for its cdf $F_T(t)$.

39.2 Find an expression for its ccdf $\tilde{F}_T(t)$.

39.3 Find an expression for its hazard function $h_T(t)$.

39.4 What is its mean μ_T?

The hazard function is a constant, so knowing that the random variable is yet to occur, doesn't us give any information.

Memoryless Random Variable.
A random variable is said to be **memoryless** if

$$\Pr(T > t + s | T > t) = \Pr(T > s).$$

39.5 Show that the Exponential is memoryless.

© Bernardo Galvão-Sousa, 2026

Backblaze is a cloud storage company that uses thousands of hard drives.[a]

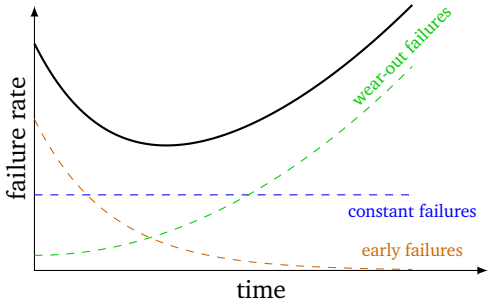

The failure rate for a hard drive, also known as hazard rate, is composed of three terms:

When we add the three terms, we get a *bathtub* curve.

Should Backblaze always use the hard drives with the longest mean time between failures (MTBF)?

40.1 Suppose that there are N hard drive types, each with a known fixed cost c_n, a known profit p_n per unit time that hard drive is operational, and a random lifetime T_n with a known distribution. Backblaze has limited storage, so they can only have M hard drives. If they use x_n drives of type n, what is their profit function?

40.2 What is their expected profit?

40.3 If they choose to maximize the expected profit, what is the solution?

[a] They publish data on their hard drives `https://www.backblaze.com/b2/hard-drive-test-data.html`.

© Bernardo Galvão-Sousa, 2026

This means that they will *put all their eggs in one basket*!

This is a risky strategy. Especially if hard drives with long-lives have a large variance in those lives.

Backblaze Q2 2024 Annualized Failure Rates

Drive models as of 6/30/2024 with > 100 drives and > 10,000 drive days for Q2 2024

MFR	Model	Size (TB)	Drive Count	Avg. Age (Months)	Drive Days	Drive Failures	Q2 2024 AFR
WDC	WUH722222ALE6L4	22	13,140	3.6	878,867	33	1.37%
Seagate	ST16000NM002J	16	462	19.7	41,202	-	0.00%
WDC	WUH721816ALE6L4	16	26,467	15.3	2,407,414	26	0.39%
Seagate	ST16000NM001G	16	33,411	22.8	2,995,255	68	0.83%
Toshiba	MG08ACA16TA	16	38,803	13.7	3,517,575	114	1.18%
Toshiba	MG08ACA16TE	16	5,936	32.4	540,962	24	1.62%
Toshiba	MG08ACA16TEY	16	5,202	30.8	464,010	22	1.73%
WDC	WUH721816ALE6L0	16	3,028	30.1	270,162	14	1.89%
Seagate	ST14000NM000J	14	139	6.3	11,635	-	0.00%
Toshiba	MG07ACA14TEY	14	710	32.1	63,896	1	0.57%
WDC	WUH721414ALE6L4	14	8,486	42.2	772,171	20	0.95%
Toshiba	MG07ACA14TA	14	37,891	43.7	3,451,376	105	1.11%
Seagate	ST14000NM001G	14	10,670	40.3	972,122	45	1.69%
Seagate	ST14000NM0138	14	1,363	42.9	124,708	16	4.68%
Seagate	ST12000NM001G	12	13,183	41.0	1,197,765	39	1.19%
HGST	HUH721212ALE600	12	2,580	56.2	232,648	11	1.73%
Seagate	ST12000NM0008	12	19,300	50.4	1,758,710	122	2.53%
HGST	HUH721212ALE604	12	13,115	38.8	1,195,749	94	2.87%
Seagate	ST12000NM000J	12	473	5.2	35,204	4	4.15%
HGST	HUH721212ALN604	12	10,496	60.5	957,573	188	7.17%
Seagate	ST12000NM0007	12	1,096	55.3	101,292	33	11.89%
Seagate	ST10000NM0086	10	1,073	78.4	98,280	12	4.46%
HGST	HUH728080ALE600	8	1,097	74.0	100,003	3	1.09%
Seagate	ST8000NM000A	8	247	17.1	21,380	1	1.71%
Seagate	ST8000DM002	8	9,173	92.6	836,716	41	1.79%
Seagate	ST8000NM0055	8	13,726	80.9	1,255,225	95	2.76%
HGST	HMS5C4040BLE640	4	9,776	92.2	898,707	7	0.28%
HGST	HMS5C4040ALE640	4	767	90.4	83,549	1	0.44%
Seagate	ST4000DM000	4	2,576	99.5	292,534	58	7.24%
		Totals	**284,386**		**25,576,690**	**1,197**	**1.71%**

Backblaze

To account for this, we can add a constraint that the variance of the profit σ_P^2 not be too large. This will result in a more diverse selection of hard drives. Unfortunately, for most hard drive lifetime distributions, this constraint is non-linear in the decision variables.

© Bernardo Galvão-Sousa, 2026

Poisson Process.

The most famous stochastic process is the **Poisson Process** to count events.

It assumes that:

- The events are randomly distributed
- It is memoryless: all t's are equal. The probability of an event happening doesn't depend on t
- Events cannot un-occur, so counting only increases.

Let $N(t)$ be the (random) number of events that have occurred up to time t. Because events are memoryless, this means that the random times between events T are **exponentially distributed** with pdf

$$f_T(t) = \gamma e^{-\gamma t}.$$

Has we have seen in exercise 39:

- The cdf is $F_T(t) = 1 - e^{-\gamma t}$ and the ccdf is $\tilde{F}_T(t) = e^{-\gamma t}$
- The hazard function is $h_T(t) = \gamma$ a constant.

Start with $N(0) = 0$ and define $p_n(t) = \Pr(N(t) = n)$, the probability that n events have occurred up to time t.

41.1 What is $p_n(0)$?

41.2 Take $n = 0$. Explain in words why $p_0(t) = \tilde{F}_T(t)$.

41.3 A different approach:

$$\underbrace{\frac{dp_0}{dt}(t)}_{\substack{\text{change in prob}\\ \text{that } N(t)=0}} = + \underbrace{0}_{\text{can never increase}} - \underbrace{p_0(t)h_T(t)}_{\substack{\text{decreases if } N \text{ was 0}\\ \text{and an event occurs}}}$$

Solve this differential equation to find $p_0(t)$.

41.4 For $n > 0$, we can find an ODE in a similar way. The change in probability that $N(t) = n$:

(a) decreases if ...

(b) increases if ...

41.5 Obtain an ODE and show that $p_n(t) = \frac{(\gamma t)^n}{n!} e^{-\gamma t}$ is a solution.

41.6 Show that it is normalized, i.e. $\sum_{n=0}^{\infty} p_n(t) = 1$.

41.7 Calculate its mean $\sum_{n=0}^{\infty} n p_n(t)$.

© Bernardo Galvão-Sousa, 2026

Poisson Process.

We usually denote $\lambda = \gamma t$ and so, from exercise 41, we have:

$$\Pr(N = k) = \frac{\lambda^k}{k!} e^{-\lambda},$$

Its mean is λ and so is the variance.

You can watch these two videos to get a better idea of what is $p_n(t)$: `https://youtu.be/3z-M6sbGIZ0` and `https://youtu.be/Jkr4FSrNEVY`

© Bernardo Galvão-Sousa, 2026

Aquarium Problem[a].
A pet store sells large aquariums. They sell approximately **one aquarium per week** (call this the parameter λ).
Not wanting to maintain too much stock (the aquariums are large and fragile), the store orders 3 aquariums at the end of the week if they are completely out of stock.
How many missed sales result from this policy?

[a] based on a problem from Meerschaert's 'Mathematical Modeling'.

Let

- X_n = number of aquariums in stock at the beginning of week n
- D_n = number of aquariums demanded in week n

Any available aquariums that are demanded are purchased and assume that when the store orders aquariums, they arrive right away.

42.1 Why is X_n random?

42.2 Assume that D_n is Poisson distributed. Why is this reasonable?

42.3 Then what is $\Pr(D_n = k)$?

42.

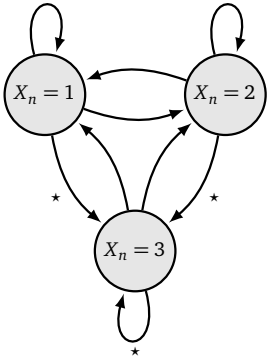

4 There are only 3 states of X_n: 1, 2, 3.

The following diagram shows the possible changes in stock from one week to the next.

Complete the following diagram with the probability of transitioning from one state to another for all the arrows except the ones marked with $\star$.

42.5 For the remaining arrows, marked with $\star$, observe that if there is one aquarium in inventory and 2, 3, or more clients come, then the store will only be able to sell one of them and order new aquariums, so at the beginning of next week there will be 3 aquariums. Because of this, complete the remaining $\star$ arrows by using the complementary probability.

© Bernardo Galvão-Sousa, 2026

42.6 Create a transition matrix $\mathcal{P}$ with

- P_{ij} = probability of transitioning from state i to j

42.7 Let

$$\vec{\pi}_n = \begin{bmatrix} \Pr(X_n = 1) \\ \Pr(X_n = 2) \\ \Pr(X_n = 3) \end{bmatrix}$$

Find a relation between $\vec{\pi}_{n+1}$ and $\vec{\pi}_n$.

42.8 Use `aquarium.ipynb` to approximate the solution for the long term states. Interpret the results.

42.9 The original question was about how much business is the store missing. Write the expected percentage of weeks when the store lost at least one sale as a probability.

42.10 Calculate W:

$$\begin{aligned} W &= \lim_{n\to\infty} \Pr(D_n > X_n) \\ &= \lim_{n\to\infty} \sum_{i=1}^{3} \Pr(D_n > X_n | X_n = i) \Pr(X_n = i), \end{aligned}$$

using the limiting vector $\vec{\pi}$ found. Interpret the result.

42.11 We can calculate the average lost sales too by considering:

$$L = \lim_{n\to\infty} \sum_{i=1}^{3} (D_n - i) \Pr(D_n > X_n | X_n = i) \Pr(X_n = i).$$

Calculate L, the expected number of lost aquarium sales. Interpret the results.

42.12 What is $S(L^\star, \lambda)$?

© Bernardo Galvão-Sousa, 2026

Exercise 43

Construct a Markov chain model for the heat equation interpreting it as particles randomly bumping around and averaging their temperature when they meet.

© *Bernardo Galvão-Sousa, 2026*

Stochastic Simulation. It is very rare to be able to obtain analytic results for probabilistic models, so we will study simulating them.

Discrete Event Method.
Also known as the Gillespie or Stochastic simulation algorithm.
In this method, pseudo-random numbers determine the times of each event and the simulation progresses by jumping to the time of the first event, updating the state according to the event, sampling new times for the events, and repeating. This produces an exact realization of the stochastic process.
This method will be slow if there are lots of events.

τ-leaping Method.
Similarly to Euler's method for ODEs, we take a fixed time step Δt (usually it is denoted by τ) and decide independently how many of each event occurred. This is an approximation in that as events occur during the finite time step, the rates should have changed, but were not.
This method will be slow if many steps do not result in any events.

Here is some code simulating an Exponential Distribution using each method.

- `numerical-stochastic.ipynb`

© Bernardo Galvão-Sousa, 2026

Exercise 45

Recall Exercise 42.

45.1 Using the Jupyter Notebook `aquarium-MonteCarlo.ipynb`, simulate the aquarium problem.

45.2 The store is considering an alternative re-stocking policy: when the stock is down to 1 aquarium, they flip a coin and decide whether to re-stock to 3 aquariums or not.

Simulate this new store policy in the same Jupyter Notebook and compare the results.

45.3 Run the last part of the Jupyter Notebook to combine the results of these two policies. You need to add titles and legends to the graphs, and labels to the $x-$ and $y-$ axes. Compare the results.

45.4 Create an economic model for the store that includes: profit from each aquarium sale, stocking cost per aquarium in stock, shipping cost when re-ordering new aquariums.

Evaluate which of the previous two policies is better.

© *Bernardo Galvão-Sousa, 2026*

Recall the SIR model:

$$\frac{dS}{dt} = -\beta SI$$
$$\frac{dI}{dt} = \beta SI - \gamma I$$
$$\frac{dR}{dt} = \gamma I$$

We now want to create a stochastic simulation for the same model:

- A *susceptible* individual becomes *infected* with probability βI per unit time;
- An *infected* individual becomes *recovered* with probability γ per unit time.

An *event* happens when one of these two changes of circumstances happens and we assume that the time between events is *memoryless*, hence it should be *exponentially* distributed with the appropriate rate.

Since the number of infected individuals changes with every event, the rate will need to be updated with each event.

46.1 Explain why the *discrete event* method will give a better approximation than the τ-*leaping* method.

46.2 We are expecting lots of events, so we will use the τ-leaping method. we use the binomial distribution (the discrete version of the Poisson distribution) to determine whether an individual became infected or not. Then complete the following for **one time step** of length Δt:

- Pr(new infectives$= k$) $=$
- Pr(new recovereds$= k$) $=$

46.3 Create a simulation for $t \in [0, 10]$ and $\Delta t = 0.1$ with:

- Initial population: $S_0 = 99$, $I_0 = 1$, $R_0 = 0$
- Infection rate: $\beta = 0.1$ (which means $R_0 = 10$)
- Recovery rate: $\gamma = 1$

46.4 Compare the differences with the deterministic continuous model.

© Bernardo Galvão-Sousa, 2026

Monte Carlo Simulations and their accuracy.

The simulations we have done with the aquarium and SIR models are called Monte Carlo simulations. These rely on running the simulations again and again, which can take a long time. To compare the accuracy with other numerical methods:

- Monte Carlo has square-root convergence: To be 2x more accurate, we need to run it 4x more
- Euler has linear convergence: To be 2^1x more accurate, we need to run it 2x more
- Runge-Kutta 4 has 4th order convergence: To be 2^4x more accurate, we need to run it 2x more

They can be very convenient though to run through examples and try different strategies, e.g. for the aquarium store, changing the re-stocking policy required 1-2 different lines of coding.

© *Bernardo Galvão-Sousa, 2026*

Optimization with Stochastic Simulation.
We want to continue on the idea of Exercise 45.4.
We assume the following:

1. Each delivery has a cost $\$d$ independent of the number of aquariums shipped.
2. Each sale has a profit of $\$s$.
3. Each item in inventory has a small probability ρ of being damaged during the week and that would incur as a cost of $\$c$. The aquariums are damaged independently, so the number of damaged aquariums is binomial $K \sim B(X_n, \rho)$.

We want to optimize the profit.

48.1 What is the formula for the profit on week n with inventory X_n and demand D_n?

48.2 Let policy $p(x)$ be the number of aquariums that are reordered when there x aquariums in stock. What are all the possible values $p(x)$? How many possible policies are there?

48.3 If the store had a maximum of m aquariums in stock (instead of 3), how many different policies are there?

48.4 We can reduce these numbers, because the cost of ordering new aquariums is fixed and doesn't depend on how many aquariums are ordered.

So if we're willing to re-order to a certain stock L when the stock is x: $p(x) =?$ then for $y < x$, we should have $p(y) =?$

48.5 Based on the previous property, how many policies are there for a maximum of m aquariums?

© Bernardo Galvão-Sousa, 2026

Welford's Algorithm.

Suppose that the samples for the weekly profit are R_n for $n = 1, 2, \ldots$.

We compute two sequences μ_n and V_n to estimate the mean and variance of R.

The algorithm is given by:

$\mu_0 = V_0 = 0$;

forall $n \in \{1, 2, \ldots\}$ **do**

  $\delta_n = R_n - \mu_{n-1}$;

  $\mu_n = \mu_{n-1} + \frac{\delta_n}{n}$;

  $\delta'_n = R_n - \mu_n$;

  $V_n = V_{n-1} + \delta_n \delta'_n$;

end

Under some conditions on the random variable R:

- μ_n will converge to the mean of R;
- $\frac{V_n}{n}$ will converge to the variance of R.

We should ignore the first few weeks to make sure that we are sampling from the steady state distribution of profits.

We can now estimate the long term profit by simulating the Markov decision process for each policy.

- We can reduce the sampling error by simulating for a large number of weeks (instead of simulating several times).
- We can use Welford's algorithm to estimate the mean weekly profit and its variance.
- Even though Welford's algorithm reduces the computations needed to calculate the mean and variance, we still need to run the simulation for each possible policy and each week.

48.5 Use Welford's algorithm to calculate all mean and variance of the profit for all the possible policies with $m = 3$ (the original setting). Use the following values:

- $\lambda = 1$ expected customer per week
- Delivery cost $d = \$5$ and sale profit $s = \$20$
- Damage probability $\rho = 0.01$ and cost $c = \$60$

What is the best policy?

© Bernardo Galvão-Sousa, 2026

Q-learning Algorithm.

Let $Q(x,a)$ be the expected profit for the upcoming week with an inventory of x in the previous week and ordering a aquariums. We call this function the *quality of state x with action a*.
The optimal policy for state x is the action with the best quality: $p(x) = \text{argmax}_a Q(x,a)$.
We are going to determine $Q(s,a)$ using iterative refinement during a stochastic simulation of this Markov decision process.

---

for each week n **do**

$a_n =$ random action

$$R_n = \underbrace{s\min(D_n, X_n)}_{\text{profit from sales}} - \underbrace{d(a_n > 0)}_{\text{delivery cost}} - \underbrace{cK_n}_{\text{damage cost}} \qquad \text{(reward/profit for the week)}$$

$$Q(X_n, a_n) \leftarrow (1-\alpha_n)Q(X_n, a_n) + \alpha_n\left(R_n + \gamma \max_a Q(X_{n+1}, a)\right)$$

end

The parameter α_n (*learning rate*) expresses the importance of the most recent observation relative to the prior knowledge represented in the current value of the quality function. We want $\alpha_n \to 0$ as the quality function converges.
The parameter γ (*discount factor*) expresses the notion that rewards later are worth less than rewards now. Since our process goes on forever, we want $\gamma < 1$ to endure convergence, otherwise the total rewards would grow indefinitely.

© Bernardo Galvão-Sousa, 2026

Exercise 49

Let us now implement the Q-learning algorithm to calculate the optimal policies for different cases.

49.1 Use `aquarium-Qlearn.ipynb` to calculate the quality of state matrix Q for the original case $m = 3$, $\rho = 0.01$.

49.2 Use this to deduce the best policy in this case.

49.3 Use the same process to deduce the optimal policies for the cases $m \in \{1, \ldots 7\}$ and $\rho \in \{0.01, 0.03, 0.05\}$.

49.4 Deduce the best policy with an epsilon-greedy Q-learning algorithm: instead of choosing a random action in each iteration, do the following

- Choose the action with best quality with probability $1 - \varepsilon$
- Choose a random action with probability ε

49.5 Deduce the best policy with an epsilon-greedy Q-learning algorithm with a decaying learning rate: the parameter ε decays to zero as we run more and more iterations.

© Bernardo Galvão-Sousa, 2026