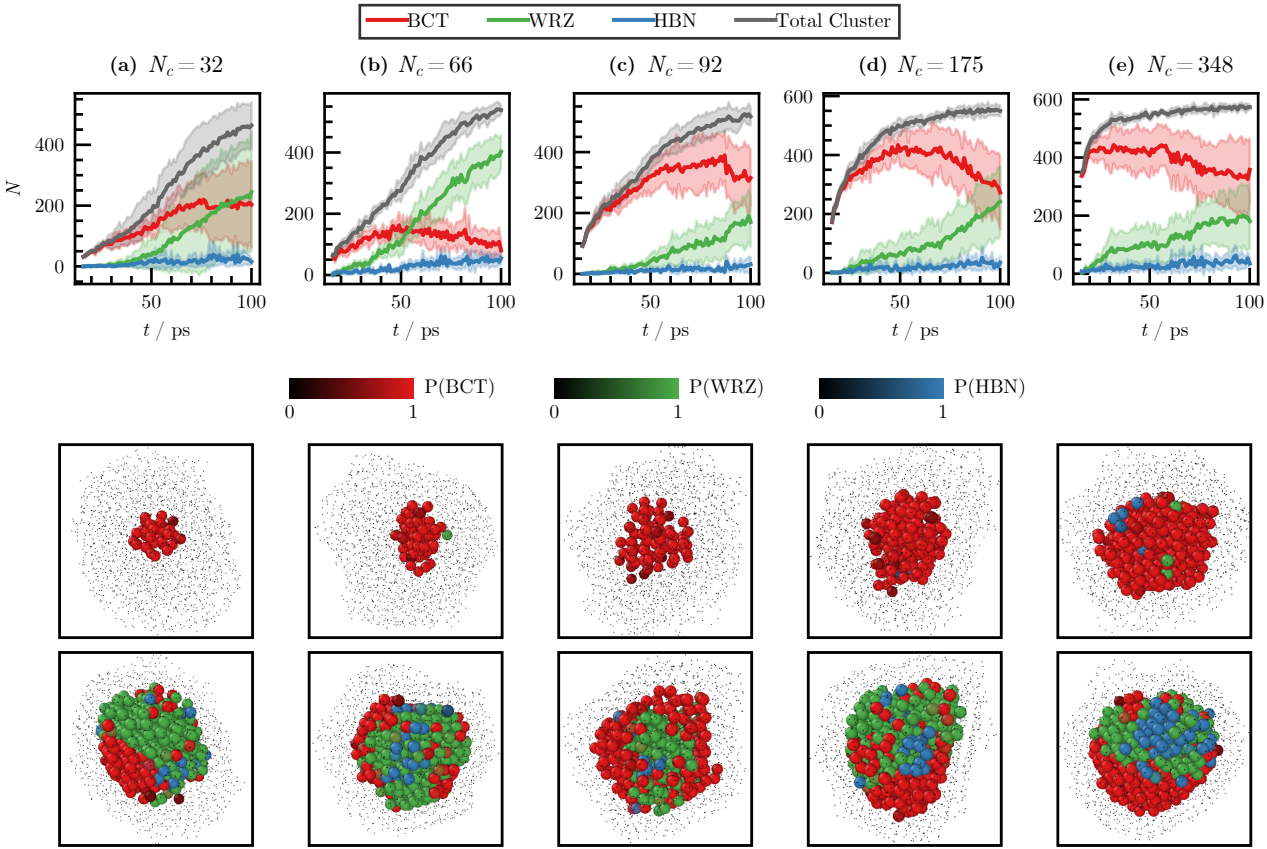
BCT
WRZ
HBN
Total Cluster
(a) $N_c = 32$
(b) $N_c = 66$
(c) $N_c = 92$
(d) $N_c = 175$
(e) $N_c = 348$
N
t / ps
P(BCT)
P(WRZ)
P(HBN)
0
1