Chapter 6
Vectors and Scalars

6.1 Introduction:

In this chapter we shall use the ideas of the plane to develop a new mathematical concept, vector. If you have studied physics, you have encountered this concept in that part of physics concerned with forces and equilibrium.

Physicists were responsible for first conceiving the idea of a vector, but the mathematical concept of vectors has become important in its own right and has extremely wide application, not only in the sciences but in mathematics as well.

6.2 Scalars and Vectors:

A quantity which is completely specified by a certain number associated with a suitable unit without any mention of direction in space is known as scalar. Examples of scalar are time, mass, length, volume, density, temperature, energy, distance, speed etc. The number describing the quantity of a particular scalar is known as its magnitude. The scalars are added subtracted, multiplied and divided by the usual arithmetical laws.

A quantity which is completely described only when both their magnitude and direction are specified is known as vector. Examples of vector are force, velocity, acceleration, displacement, torque, momentum, gravitational force, electric and magnetic intensities etc. A vector is represented by a Roman letter in bold face and its magnitude, by the same letter in italics. Thus **V** means vector and V is magnitude.

6.3 Vector Representations:

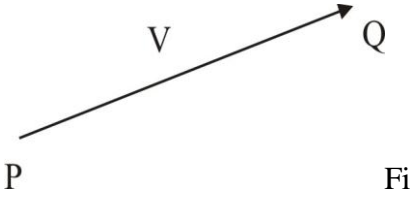

Fig. 1

A vector quantity is represented by a straight line segment, say $\overrightarrow{PQ}$. The arrow head indicate the direction from P to Q. The length of the Vector represents its magnitude. Sometimes the vectors are represented by single letter such as V or $\vec{V}$. The magnitude of a vector is denoted by |V| or by just **V**, where | $\vec{V}$ | means modulus of $\vec{V}$ which is a positive value

6.4 Types of Vectors:

1. Unit Vector:

A vector whose magnitude is unity i.e., 1 and direction along the given vector is called a unit Vector. If $\vec{a}$ is a vector then a unit vector in the direction of $\vec{a}$, denoted by $\hat{a}$ (read as a cap), is given as,

$$\hat{a} = \frac{\vec{a}}{|a|} \quad \text{or} \quad \vec{a} = |a|\,\hat{a}$$

2.

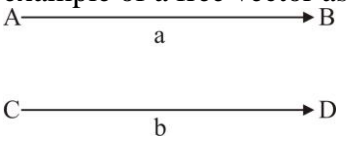

Free Vector:

A vector whose position is not fixed in space. Thus, the line of action of a free vector can be shifted parallel to itself. Displacement is an example of a free vector as shown in figure 1:

3. Localized or Bounded Vectors:

A vector which cannot be shifted parallel to itself, i.e., whose line of action is fixed is called a localized or bounded vector. Force and momentum are examples of localized vectors.

4.

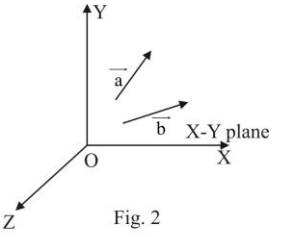

Fig. 2

Coplanar Vectors:

The vectors which lies in the same plane are called coplanar vectors, as shown in Fig. 2.

5.

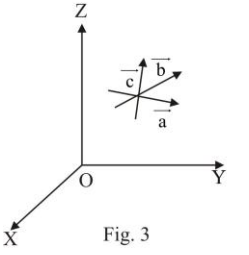

Fig. 3

Concurrent Vectors:

The vectors which pass through the common point are called concurrent vectors. In the figure no.3 vectors $\vec{a}$, $\vec{b}$ and $\vec{c}$ are called concurrent as they pass through the same point.

6.

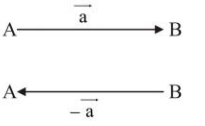

Fig. 4

7. Null or Zero Vector:

Negative of a Vector:

The vector which has the same magnitude as the vector $\vec{a}$ but opposite in direction to $\vec{a}$ is called the negative to $\vec{a}$. It is represented by $-\vec{a}$. Thus of $\overrightarrow{AB} = -\vec{a}$ then $\overrightarrow{BA} = -\vec{a}$

It is a vector whose magnitude is zero. We denote the null vector by O. The direction of a zero vector is arbitrary.

The vectors other than zero vectors are proper vectors or non-zero vectors.

8. Equal Vectors:

Two vectors $\vec{a}$ and $\vec{b}$ are said to be equal if they have the same magnitude and direction. If $\vec{a}$ and $\vec{b}$ are equal vectors then $\vec{a} = \vec{b}$

9. Parallel and Collinear Vectors:

The vectors $\vec{a}$ and $\vec{b}$ are parallel if for any real number n,

$\vec{a} = n\,\vec{b}$. If

(i) $n > 0$ then the vectors $\vec{a}$ and $\vec{b}$ have the same direction.

(ii) $n < 0$ then $\vec{a}$ and $\vec{b}$ have opposite directions.

Now, we can also define collinear vectors which lie along the same straight line or having their directions parallel to one another.

10. Like and Unlike Vectors:

The vectors having same direction are called like vectors and those having opposite directions are called unlike vectors.

11.

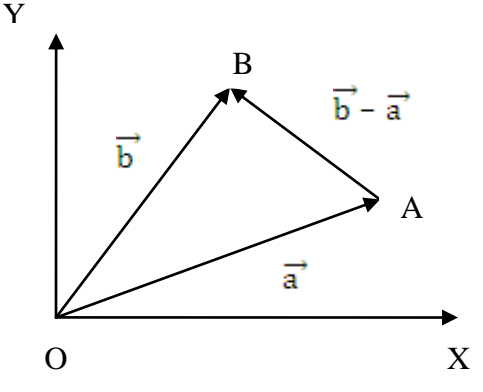

Fig. 5

Position Vectors (PV):

If vector $\overrightarrow{OA}$ is used to specify the position of a point A relative to another point O. This $\overrightarrow{OA}$ is called the position vector of A referred to O as origin. In the figure 4 $\vec{a} = \overrightarrow{OA}$ and $\overrightarrow{OB} = \vec{b}$ are the position vector (P.V) of A and B respectively. The vector $\overrightarrow{AB}$ is determined as follows:

By the head and tail rules,

$\overrightarrow{OA} + \overrightarrow{AB} = \overrightarrow{OB}$

Or $\overrightarrow{AB} = \overrightarrow{OB} - \overrightarrow{OA} = \vec{b} - \vec{a}$

6.5 Addition and Subtraction of Vectors:

1. Addition of Vectors:

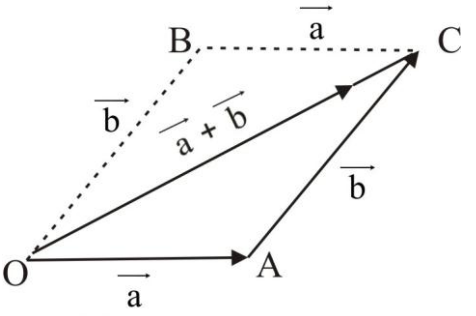

Fig. 6

Suppose $\vec{a}$ and $\vec{b}$ are any two vectors. Choose point A so that $\vec{a} = \overrightarrow{OA}$ and choose point C so that $\vec{b} = \overrightarrow{AC}$. The sum, $\vec{a} + \vec{b}$ of $\vec{a}$ and $\vec{b}$ is the vector is the vector $\overrightarrow{OC}$. Thus the sum of two vectors $\vec{a}$ and $\vec{b}$ is performed by the Triangle Law of addition.

2. Subtraction of Vectors:

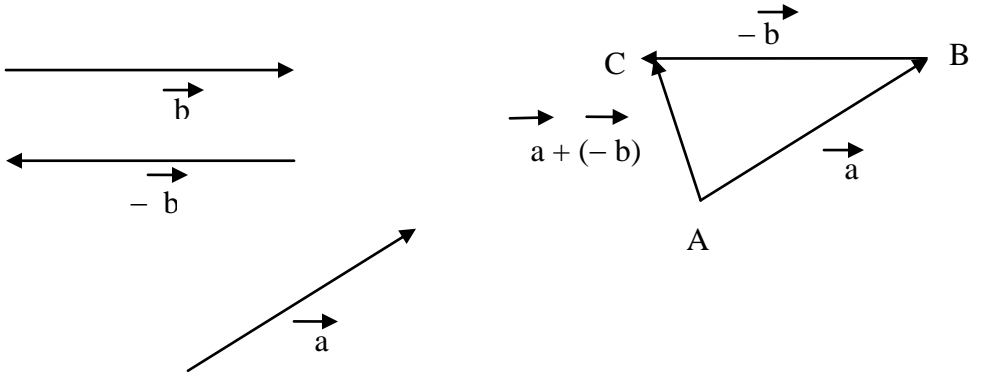

Fig . 7

Properties of Vector Addition:

If a vector $\vec{b}$ is to be subtracted from a vector $\vec{a}$, the difference vector $\vec{a} - \vec{b}$ can be obtained by adding vectors $\vec{a}$ and $-\vec{b}$.

The vector $-\vec{b}$ is a vector which is equal and parallel to that of vector but its arrow-head points in opposite direction. Now the vectors $\vec{a}$ and $-\vec{b}$ can be added by the head-to-tail rule. Thus the line $\overline{AC}$ represents, in magnitude and direction, the vector $\vec{a} - \vec{b}$.

i.

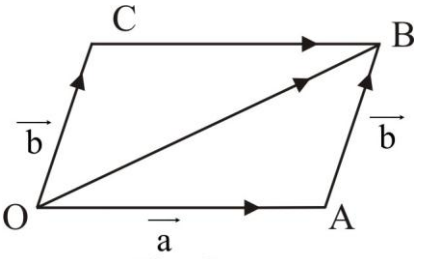

Fig. 8

(ii) Vectors Addition is Associative:

Vector addition is commutative

i.e., $\vec{a} + \vec{b} = \vec{a} + \vec{b}$ where $\vec{a}$ and $\vec{b}$ are any two vectors.

i.e. $\left(\vec{a}+\vec{b}\right)+\vec{c}=\vec{a}+\left(\vec{b}+\vec{c}\right)$

where $\vec{a}$, $\vec{b}$ and $\vec{c}$ are any three vectors.

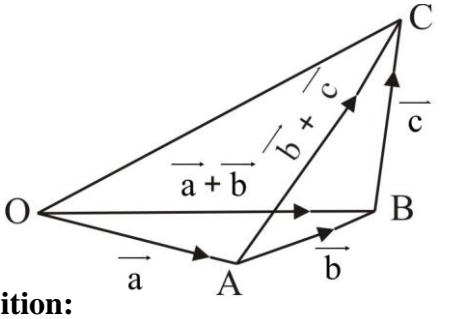

Fig.9

(iii) $\vec{O}$ is the identity in vectors addition:

For every vector $\vec{a}$

$\vec{a}+\vec{O}=\vec{a}$

Where $\vec{O}$ is the zero vector.

Remarks: Non-parallel vectors are not added or subtracted by the ordinary algebraic Laws because their resultant depends upon their directions as well.

6.6 Multiplication of a Vector by a Scalar:

If $\vec{a}$ is any vectors and K is a scalar, then $K\vec{a}=\vec{a}K$ is a vector with magnitude $|K|.|a|$ i.e., $|K|$ times the magnitude of $\vec{a}$ and whose direction is that of vector $\vec{a}$ or opposite to vector $\vec{a}$ according as K is positive or negative resp. In particular $\vec{a}$ and $-\vec{a}$ are opposite vectors.

Properties of Multiplication of Vectors by Scalars:

1. The scalar multiplication of a vectors satisfies

$$m(n\vec{a})=(mn)\vec{a}=n(m\vec{a})$$

2. The scalar multiplication of a vector satisfies the distributive laws

i.e., $(m+n)\vec{a}=m\vec{a}+n\vec{a}$

and $m(\overrightarrow{a} + \overrightarrow{b}) = m\overrightarrow{a} + m\overrightarrow{b}$

Where m and n are scalars and $\overrightarrow{a}$ and $\overrightarrow{b}$ are vectors.

6.7 The Unit Vectors i, j, k (orthogonal system of unit Vectors):

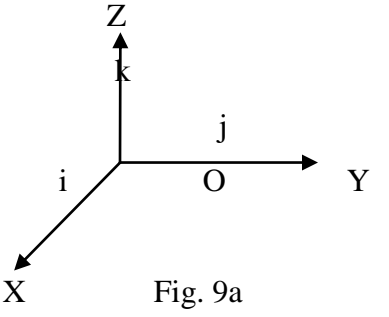

Fig. 9a

Let us consider three mutually perpendicular straight lines OX, OY and OZ. These three mutually perpendicular lines determine uniquely the position of a point. Hence these lines may be taken as the co-ordinates axes with O as the origin.

We shall use i, j and k to denote the Unit Vectors along OX, OY and OX respectively.

6.8 Representation of a Vector in the Form of Unit Vectors i, j and k.

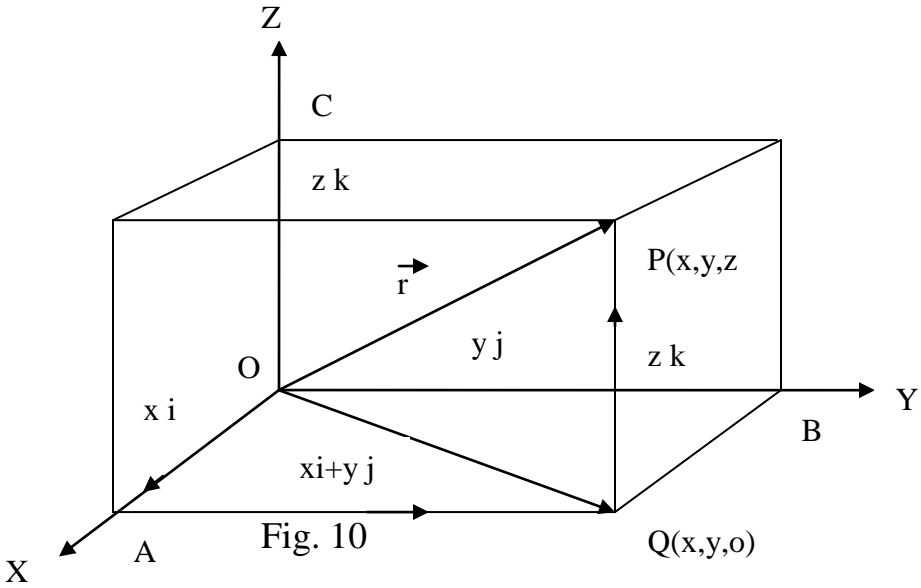

Fig. 10

Let us consider a vector $\overrightarrow{r} = \overrightarrow{OP}$ as shown in fig. 11. Then x i, y j and z k are vectors directed along the axes,

$$\overrightarrow{OQ} = \overrightarrow{OA} + \overrightarrow{AQ} = \overrightarrow{OA} + \overrightarrow{OB} \quad \text{because}$$

and $\overrightarrow{OQ} = xi + yi$

Because $\overrightarrow{QP} = zk$

$\overrightarrow{OP} = \overrightarrow{OQ} + \overrightarrow{QP}$

and $\overrightarrow{r} = \overrightarrow{OP} = xi + yj + zk$

Here the real numbers x, y and z are the components of Vector $\overrightarrow{r}$ or the co-ordinates of point P in the direction of OX, OY and OZ respectively. The vectors xi, yj and zk are called the resolved parts of the vector $\overrightarrow{r}$ in the direction of the Unit vectors i, j and k respectively.

6.9 Components of a Vector when the Tail is not at the Origin:

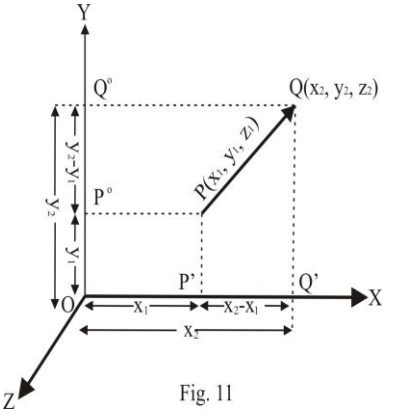

Fig. 11

Consider a vector $\vec{r} = \overrightarrow{PQ}$ whose tail is at the point $P(x_1, y_1, z_1)$ and the head at the point $Q(x_2, y_2, z_2)$. Draw perpendiculars PP′ and QQ′ on x-aixs.

$P'Q' = x_2 - x_1$ = x-component of $\vec{r}$

Now draw perpendiculars PP^o and QQ^o on y-axis.

Then $P^oQ^o = y_2 - y_1$ = y-component of $\vec{r}$

Similarly $z_2 - z_1$ = z-component of $\vec{r}$

Hence the vector $\vec{r}$ can be written as,

$\vec{r} = \overrightarrow{PQ} = (x_2 - x_1)i + (y_2 - y_1)j + (z_2 - z_1)k$

Or, $\vec{r} = \overrightarrow{PQ} = (x_2 - x_1, y_2 - y_1, z_2 - z_1)$

6.10 Magnitude or Modulus of a Vector:

Suppose x, y and z are the magnitude of the vectors $\overrightarrow{OA}$, $\overrightarrow{OB}$ and $\overrightarrow{OC}$ as shown in fig. 10.

In the right triangle OAQ, by Pythagorean Theorem

$$OQ^2 = x^2 + y^2$$

Also in the right triangle OQP, we have

$$OP^2 = OQ^2 + QP^2$$

$$OP^2 = x^2 + y^2 + z^2$$

Or $$\left|\overrightarrow{r}\right| = |OP| = \sqrt{x^2 + y^2 + z^2}$$

Thus if $\overrightarrow{r} = \overrightarrow{PQ} = xi + yj + zk$

Then , its magnitude is

$$\left|\overrightarrow{r}\right| = \sqrt{x^2 + y^2 + z^2}$$

If $\overrightarrow{r} = (x_2 - x_1)i + (y_2 - y_1)j + (z_2 - z_1)k$

Then $$\left|\overrightarrow{r}\right| = \sqrt{(x_2 - x_1)^2 + (y_2 - y_1)^2 + (z_2 - z_1)^2}$$

Example 1:

If $P_1 = P(7, 4, -1)$ and $P_2 = P(3, -5, 4)$, what are the components of P_1P_2? Express $\overrightarrow{P_1\ P_2}$ in terms of i, j and k.

Solution:

x-component of $P_1\ P_2 = x_2 - x_1 = 3 - 7 = -4$

y-component of $P_1\ P_2 = y_2 - y_1 = -5 - 4 = -9$

and z-component of $P_1\ P_2 = z_2 - z_1 = 4 - (-1) = 5$

also $$\overrightarrow{P_1\ P_2} = (x_2 - x_1)i + (y_2 - y_1)j + (z_2 - z_1)k$$

$$\overrightarrow{P_1\ P_2} = -4i - 9j + 5k$$

Example 2: Find the magnitude of the vector

$$\left|\overline{u}\right| = \frac{3}{5}i - \frac{2}{5}j + \frac{2\sqrt{3}}{5}k$$

Solution:

$$\left|\overline{u}\right| = \sqrt{\left(\frac{3}{5}\right)^2 + \left(-\frac{2}{5}\right)^2 + \left(\frac{2\sqrt{3}}{5}\right)^2}$$

$$= \sqrt{\frac{9}{25} + \frac{4}{25} + \frac{12}{25}} = \sqrt{\frac{25}{25}}$$

$$\left|\overline{u}\right| = 1$$

Note: Two vectors are equal if and only if the corresponding components of these vectors are equal relative to the same co-ordinate system.

Example 3:

Find real numbers x, y and z such that

$xi + 2yj - zk + 3i - j = 4i + 3k$

Solution:

Since $(x + 3)i + (2y - 1)j + (-z)k = 4i + 3k$

Comparing both sides,we get

$x + 3 = 4,\ 2y - 1 = 0,\qquad -z = 3$

$x = 1,\ \ y = \frac{1}{2}\ ,\ \ z = -3$

Note 2: If $\overrightarrow{r_1} = x_1 i + y_1 j + z_1 k$

$\overrightarrow{r_2} = x_2 i + y_2 j + z_2 k$

Then the sum vector =

$$\overrightarrow{r_1} + \overrightarrow{r_2} = (x_1 + x_2)i + (y_1 + y_2)j + (z_1 + z_2)k$$

Or $$\overrightarrow{r_1} + \overrightarrow{r_2} = (x_1 + x_2, y_1 + y_2, z_1 + z_2)$$

Example 4:

$\overrightarrow{a} = 3i - 2j + 5k$ and $\overrightarrow{b} = -2i - j + k$.

Find $2\overrightarrow{a} - 3\overrightarrow{b}$ and also its unit vector.

Solution:

$$\begin{aligned} 2\overrightarrow{a} - 3\overrightarrow{b} &= 2(3i - 2j + 5k) - 3(-2i - j + k) \\ &= 6i - 4j + 10k + 6i + 3j - 3k \\ &= 12i - j + 7k \end{aligned}$$

If we denote $2\overrightarrow{a} - 3\overrightarrow{b} = \overrightarrow{c}$, then $\overrightarrow{c} = 12i - j + 7k$

and $|\vec{c}| = \sqrt{12^2 + (-1)^2 + 7^2} = \sqrt{144 + 1 + 49} = \sqrt{194}$

Therefore, $$\hat{c} = \frac{\overrightarrow{c}}{|c|} = \frac{12i - j + 7k}{\sqrt{194}}$$

$$\hat{c} = \frac{12}{\sqrt{194}}i - \frac{1}{\sqrt{194}}j + \frac{1}{\sqrt{194}}k$$

Note 3: Two vectors $\vec{r_1} = x_1 i + y_1 j + z_1 k$ and $\vec{r_2} = x_2 i + y_2 j + z_2 k$ are parallel if and only if $\frac{x_1}{x_2} = \frac{y_1}{y_2} = \frac{z_1}{z_2}$.

6.11 Direction Cosines:

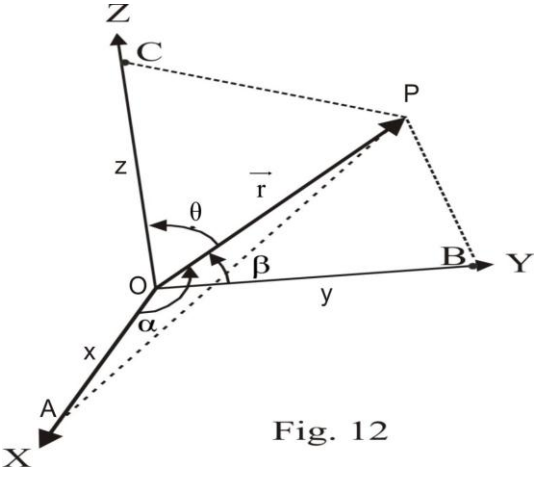

Fig. 12

Let us consider that the vector $\vec{r} = \overrightarrow{OP}$ which makes angles α, β and γ with the coordinate axes OX, OY and OZ respectively. Then Cos α, Cos β and Cos γ are called the direction cosines of the vector $\overrightarrow{OP}$. They are usually denoted by l, m and n respectively.

If $\overrightarrow{OP} = \vec{r} = xi + yj + zk$, then x, y and z are defined as the direction ratios of the vector $\vec{r}$ and $\vec{r} = \sqrt{x^2 + y^2 + z^2}$. Since the angles A, B and C are right angles (by the fig. 11), so in the right triangles.

OAP, OBP and OCP the direction cosines of $\vec{r}$ can be written as,

$$l = \cos\alpha = \frac{x}{|r|} = \frac{x}{\sqrt{x^2 + y^2 + z^2}}$$

$$m = \cos\beta = \frac{y}{|r|} = \frac{y}{\sqrt{x^2 + y^2 + z^2}}$$

and $$n = \cos\gamma = \frac{z}{|r|} = \frac{z}{\sqrt{x^2 + y^2 + z^2}}$$

Note 1: Since the unit vector $\hat{r} = \frac{\vec{r}}{|r|} = \frac{xi + yj + zk}{|r|}$

$$\hat{r} = \frac{x}{|r|}i + \frac{y}{|r|}j + \frac{z}{|r|}k$$

$$\hat{r} = \text{Cos } \alpha \text{ i} + \text{Cos } \beta \text{ j} + \text{Cos } \gamma \text{ k}$$

Or $$\hat{r} = li + mj + nk$$

Therefore the co-efficient of i, j and k in the unit vector are the direction cosines of a vector.

Note 2: $$l^2 + m^2 + n^2 = \frac{x^2}{|r|^2} + \frac{y^2}{|r|^2} + \frac{z^2}{|r|^2}$$

$$= \frac{x^2 + y^2 + z^2}{|r|^2} = \frac{x^2 + y^2 + z^2}{x^2 + y^2 + z^2} = 1$$

Example 5:

Find the magnitude and direction cosines of the vectors $3i + 7j - 4k$, $i - 5j - 8k$ and $6i - 2j + 12k$.

Solution:

Let $\overrightarrow{a} = 3i + 7j - 4k$

$\overrightarrow{b} = i - 5j - 8k$

$\overrightarrow{c} = 6i - 2j + 12k$

Now $\hat{a} = \dfrac{\overrightarrow{a}}{|a|} = \dfrac{3i + 7j - 4k}{\sqrt{74}}$

$$= \frac{3}{\sqrt{74}}i + \frac{7}{\sqrt{74}}j - \frac{4}{\sqrt{74}}k$$

So the direction cosines of $\overrightarrow{a}$ are: $\dfrac{3}{\sqrt{74}}, \dfrac{7}{\sqrt{74}}, -\dfrac{4}{\sqrt{74}}$

Similarly the direction cosines of $\overrightarrow{b}$ are: $\dfrac{1}{\sqrt{90}}, -\dfrac{5}{\sqrt{90}}, -\dfrac{8}{\sqrt{90}}$

and the direction cosines of $\overrightarrow{c}$ are: $\dfrac{6}{\sqrt{184}}, -\dfrac{2}{\sqrt{184}}, \dfrac{12}{\sqrt{184}}$

Exercise 6.1

Q.1 If $\overrightarrow{a} = 3i - j - 4k$, $b = -2i + 4j - 3k$ and $\overrightarrow{c} = i + 2j - k$.
Find unit vector parallel to $3\overrightarrow{a} - 2\overrightarrow{b} + 4\overrightarrow{c}$.

Q.2 Find the vector whose magnitude is 5 and which is in the direction of the vector $4i - 3j + k$.

Q.3 For what value of m, the vector $4i + 2j - 3k$ and $mi - j + \sqrt{3}k$ have same magnitude?

Q.4 Given the points $A = (1, 2, -1)$, $B = (-3, 1, 2)$ and $C = (0, -4, 3)$
(i) find $\overrightarrow{AB}$, $\overrightarrow{BC}$, $\overrightarrow{AC}$ (ii) Show that $\overrightarrow{AB} + \overrightarrow{BC} = \overrightarrow{AC}$

Q.5 Find the lengths of the sides of a triangle, whose vertices are $A = (2, 4, -1)$, $B = (4, 5, 1)$, $C = (3, 6, -3)$ and show that the triangle is right angled.

Q.6 If vectors 3i + j – k and λ i – 4j + 4k are parallel, find the value of λ.

Q.7 Show that the vectors 4i – 6j + 9k and –6i + 9j – $\frac{27}{2}$k are parallel.

Q.8 Find real numbers x, y and z such that
(a) 7xi + (y – 3)j + 6k = 10i + 8j – 3zk
(b) (x + 4)i + (y – 5)j + (z – 1)k = 0

Q.9 Given the vectors $\vec{a} = 3i - 2j + 4k$ and $\vec{b} = 2i + j + 3k$ find the magnitude and direction cosines of
(i) $\vec{a} - \vec{b}$ (ii) $3\vec{a} - 2\vec{b}$

Q.10 If the position vector of $\vec{A}$ and $\vec{B}$ 5i – 2j + 4k and i + 3j + 7k respectively, find the magnitude and direction cosines of $\overrightarrow{AB}$.

Answers 6.1

Q.1 $\frac{1}{\sqrt{398}}(17i - 3j - 10k)$ Q.2 $\frac{5}{\sqrt{26}}(4i - 3j + k)$

Q.3 ± 5 Q.4 $(-4, -1, 3), (3, -5, 1), (-1, -6, 4)$

Q.5 AB = AC = 3, BC = $3\sqrt{2}$ Q.6 $\lambda = -12$

Q.8 (a) $x = \frac{10}{7}$ y = 11 z = - 2 (b) x = -4 , y = 5 , z = 1

Q.9 (a) $\sqrt{11}; \frac{1}{\sqrt{11}} \; \frac{-3}{\sqrt{11}} \; \frac{1}{\sqrt{11}}$ (b) $5\sqrt{5}; \frac{1}{\sqrt{5}} \; \frac{-8}{5\sqrt{5}} \; \frac{6}{5\sqrt{5}}$

Q.10 $\sqrt{50}; \frac{-4}{\sqrt{50}}, \frac{5}{\sqrt{50}}, \frac{3}{\sqrt{50}}$

6.12 Product of Vectors:

1. Scalar Product of two Vectors:

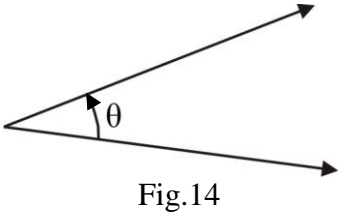

Fig.14

If $\vec{a}$ and $\vec{b}$ are non-zero vectors, and θ is the angle between them, then the scalar product of $\vec{a}$ and $\vec{b}$ is denoted by $\vec{a} \cdot \vec{b}$ and read as $\vec{a}$ dot $\vec{b}$. It is defined by the relation

$$\vec{a} \cdot \vec{b} = |a| \, |b| \cos\theta \quad \ldots\ldots\ldots\ldots \quad (1)$$

If either $\vec{a}$ or $\vec{b}$ is the zero vector, then $\vec{a} \cdot \vec{b} = 0$

Remarks:

i. The scalar product of two vectors is also called the dot product because the "." used to indicate this kind of multiplication. Sometimes it is also called the inner product.

ii. The scalar product of two non-zero vectors is zero if and only if they are at right angles to each other. For $\vec{a} \cdot \vec{b} = 0$ implies that $\cos\theta = 0$, which is the condition of perpendicularity of two vectors.

Deductions:

From the definition (1) we deduct the following:

i. If $\vec{a}$ and $\vec{b}$ have the same direction, then

$\theta = 0^o \Rightarrow \cos 0^o = 1$

$\vec{a} \cdot \vec{b} = |\vec{a}|\,|\vec{b}|$

ii. If $\vec{a}$ and $\vec{b}$ have opposite directions, then

$\theta = \pi \Rightarrow \cos\pi = -1$

$\therefore \quad \vec{a} \cdot \vec{b} = -|\vec{a}|\,|\vec{b}|$

Iii $\vec{a} \cdot \vec{b}$ will be positive if $0 \le \theta < \frac{\pi}{2}$

and negative if, $\frac{\pi}{2} < \theta \le \pi$

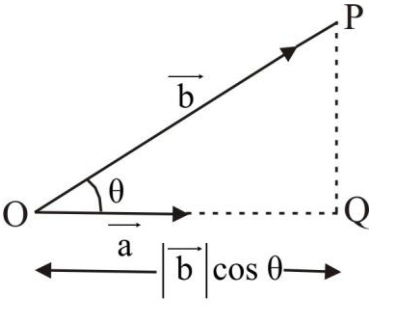

Fig. 15

iv The dot product of $\vec{a}$ and $\vec{b}$ is equal to the product of magnitude of $\vec{a}$ and the projection of $\vec{b}$ on $\vec{a}$. This illustrate the geometrical meaning of $\vec{a} \cdot \vec{b}$. In the fig. 15 $|\vec{b}|\cos\theta$ is the projection of $\vec{b}$ on $\vec{a}$.

v From the equation (1)

$$\vec{b} \cdot \vec{a} = |\vec{b}|\,|\vec{a}|\cos\theta$$

$$= |\vec{a}|\,|\vec{b}|\cos\theta$$

$$\vec{b} \cdot \vec{a} = \vec{a} \cdot \vec{b}$$

Hence the dot product is commutative.

Corollary 1:

If $\vec{a}$ be a vector, then the scalar product $\vec{a} \cdot \vec{a}$ can be expressed with the help of equation (1) as follows:

$$\vec{a} \cdot \vec{a} = |\vec{a}|\,|\vec{a}| \text{Cos } 0^o = |\vec{a}|^2$$

Or $$|\vec{a}| = = \sqrt{\vec{a} \cdot \vec{a}} \quad \ldots\ldots\ldots\ldots\ldots\ldots\ldots\ldots\ldots\ldots (2)$$

This relation gives us the magnitude of a vector in terms of dot product.

Corollary 2:

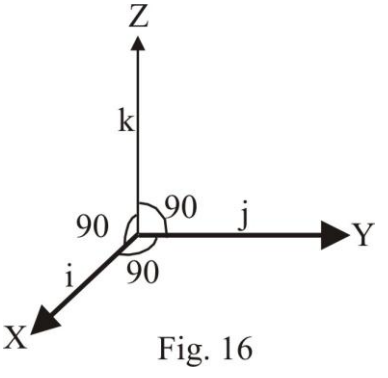

Fig. 16

Corollary 3:

If i, j and k are the unit vectors in the directions of X−, Y− and Z− axes, then from eq. (2)

$$i^2 = i.i = |i|\ |i| \text{ Cos}0^o$$
$$i^2 = 1$$

so $i^2 = j^2 = k^2 = 1$

and $i \cdot j = j \cdot i = 0$ Because $\text{Cos}90^o = 0$

$$i \cdot k = k \cdot i = 0$$
$$k \cdot i = i \cdot k = 0$$

(Analytical expression of $\vec{a} \cdot \vec{b}$)

Scalar product of two vectors in terms of their rectangular components.

For the two vectors

$$\vec{a} = a_1 i + a_2 j + a_3 k$$

and $$\vec{b} = b_1 i + b_2 j + b_3 k$$

the dot product is given as,

$$\vec{a} \cdot \vec{b} = (a_1 i + a_2 j + a_3 k) \cdot (b_1 i + b_2 j + b_3 k)$$
$$= a_1 b_1 + a_2 b_2 + a_3 b_3 \text{ as } i^2 = j^2 = k^2 = 1$$
$$\text{and } i \cdot j = j \cdot k = k \cdot i = 0$$

Also $\vec{a}$ and $\vec{b}$ are perpendicular if and only if $a_1 b_1 + a_2 b_2 + a_3 b_3 = 0$

Example 6:

If $\vec{a} = 3i + 4j - k$, $\vec{b} = -2i + 3j + k$ find $\vec{a} \cdot \vec{b}$

Solution:

$$\vec{a} \cdot \vec{b} = (3i + 4j - k) \cdot (-2i + 3j + k)$$
$$= -6 + 12 - 1$$
$$= 5$$

Example 7:

For what values of λ, the vectors $2i - j + 2k$ and $3i + 2\lambda j$ are perpendicular?

Solution:

Let $\overrightarrow{a} = 2i - j + 2k$ and $\overrightarrow{b} = 3i + 2\lambda j$

Since $\overrightarrow{a}$ and $\overrightarrow{b}$ are perpendicular,

So $\overrightarrow{a} \cdot \overrightarrow{b} = 0$

$(2i - j + 2k) \cdot (3i + 2\lambda j) = 0$

$6 - 2\lambda = 0$

Or $\lambda = 3$

Example 8:

Find the angle between the vectors $\overrightarrow{a}$ and $\overrightarrow{b}$, where $\overrightarrow{a} = i + 2j - k$ and $\overrightarrow{b} = -i + j - 2k$.

Solution:

As $\overrightarrow{a} \cdot \overrightarrow{b} = \left|\overrightarrow{a}\right|\left|\overrightarrow{b}\right| \operatorname{Cos}\theta$

Therefore $\operatorname{Cos}\theta = \dfrac{\overrightarrow{a} \cdot \overrightarrow{b}}{\left|\overrightarrow{a}\right| \cdot \left|\overrightarrow{b}\right|}$, $\overrightarrow{a} \cdot \overrightarrow{b} = -1 + 2 + 2 = 3$

$\left|\overrightarrow{a}\right| = \sqrt{1+4+1} = \sqrt{6}$, $\left|\overrightarrow{b}\right| = \sqrt{1+1+4} = \sqrt{6}$

$$\operatorname{Cos}\theta = \frac{3}{\sqrt{6}\sqrt{6}}$$

$$\operatorname{Cos}\theta = \frac{3}{6} = \frac{1}{2}$$

$$\theta = \operatorname{Cos}^{-1}\frac{1}{2} = 60^{o}$$

Example 9:

Consider the points A, B, C, D where coordinates are respectively (1, 1, 0), (−1, 1, 0), (1, −1, 0), (0, −1, 1). Find the direction cosines of AC and BD and calculate the angle between them.

Solution:

Now we have A(1, 1, 0), B(−1, 1, 0), C(1, −1, 0), D(0, −1, 1)

$\overrightarrow{a} = \overrightarrow{AC} = (1-1)i + (-1-1)j + (0-0)k = -2j$

$\therefore$ Unit vector along AC $= \dfrac{\overrightarrow{AC}}{\left|AC\right|} = \dfrac{-2j}{2} = -j$

$\therefore$ The direction cosines of AC are 0, −1, 0

Now

$$\overrightarrow{b} = \overrightarrow{BD} = (0+1)i + (-1-1)j + (1-0)k = i - 2j + k$$

Unit vector along BD = $\dfrac{\overrightarrow{BD}}{|BD|} = \dfrac{i-2j+k}{\sqrt{1+4+1}} = \dfrac{i-2j+k}{\sqrt{6}}$

$\therefore$ The direction cosines of BD are:

$$\frac{1}{\sqrt{6}}, \frac{-2}{\sqrt{6}}, \frac{1}{\sqrt{6}}$$

Let, θ be the angle between AC and BD then:

$$\text{Cos } \theta = \frac{\vec{a} \cdot \vec{b}}{|\vec{a}|\ |\vec{b}|} = \frac{\overrightarrow{AC} \cdot \overrightarrow{BD}}{|\overrightarrow{AC}|\ |\overrightarrow{BD}|}$$

$$= \frac{(-2j).(i-2j+k)}{(2)\sqrt{6}}$$

$$= \frac{(-2)(-2)}{(2)\sqrt{6}} = \frac{2}{\sqrt{6}}$$

$$\theta = \text{Cos}^{-1}\left(\frac{2}{\sqrt{6}}\right)$$

Example 10:

Show that if $|a + b| = |a - b|$ then a and b are perpendicular.

Solution:

We have $|a + b| = |a - b|$

$\therefore$ $|a + b|^2 = |a - b|^2$ taking square.

$a^2 + b^2 + 2a.b = a^2 + b^2 - 2a.b$

$4a.b = 0$ or $a.b = 0$

Hence $\bar{a}$ and $\bar{b}$ are perpendicular.

2. Vector Product:

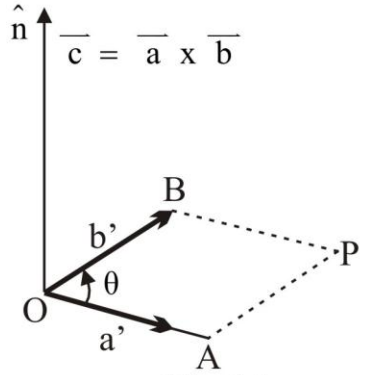

Fig. 17

If $\overrightarrow{a}$ and $\overrightarrow{b}$ are non-zero vectors and θ is the angle between $\overrightarrow{a}$ and $\overrightarrow{b}$, then the vector product of $\overrightarrow{a}$ and $\overrightarrow{b}$, denoted by $\overrightarrow{a} \times \overrightarrow{b}$, is the vector $\overrightarrow{c}$ which is perpendicular to the plane determined by $\overrightarrow{a}$ and $\overrightarrow{b}$. It is defined by the relation,

$$\overrightarrow{c} = \overrightarrow{a} \times \overrightarrow{b} = \left(|\overrightarrow{a}||\overrightarrow{b}|\text{Sin } \theta\right)n$$

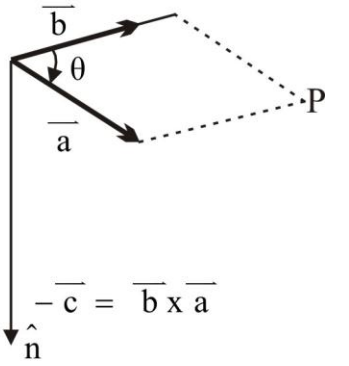

Fig. 18

Remarks:

Where $|\vec{a}||\vec{b}|\text{Sin}\,\theta$ is the magnitude of $\vec{c}$ and n is the Unit Vector in the direction of $\vec{c}$. The direction of $\vec{c}$ is determined by the right hand rule.

The vector product is also called the 'cross product' or 'Outer product' of the vectors.

If we consider $\vec{b} \times \vec{a}$, then $\vec{b} \times \vec{a}$ would be a vector which is opposite in the direction to $\vec{a} \times \vec{b}$.

Hence $\vec{a} \times \vec{b} = -\vec{b} \times \vec{a}$

Which gives that $\vec{a} \times \vec{b} \neq \vec{b} \times \vec{a}$ in general

Hence the vector product is not commutative.

Deductions:

The following results may be derived from the definition.

i. The vector product of two non-zero vectors is zero if $\vec{a}$ and $\vec{b}$ are parallel, the angle between $\vec{a}$ and $\vec{b}$ is zero. Sin $0^o = 0$, Hence $\vec{a} \times \vec{b} = 0$.

For a x b = 0 implies that $\text{Sin}\,\theta = 0$ which is the condition of parallelism of two vectors. In particular $\vec{a} \times \vec{a} = 0$. Hence for the unit vectors i, j and k,

$$i \times i = j \times j = k \times k = 0$$

ii.

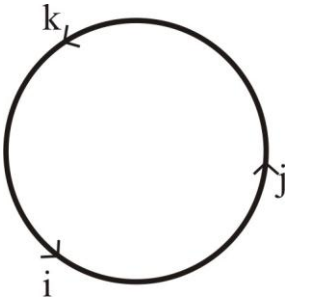

Fig. 19

If $\vec{a}$ and $\vec{b}$ are perpendicular vectors, then $\vec{a} \times \vec{b}$ is a vector whose magnitude is $|\vec{a}||\vec{b}|$ and whose direction is such that the vectors a, b, a x b form a right-handed system of three mutually perpendicular

vectors. In particular i x j = (1) (1) Sin 90° k (k being perpendicular to i and j) = k
Similarly j x i = −k, i x k = −j, k x j = −i
Hence the cross product of two consecutive unit vectors is the third unit vector with the plus or minus sign according as the order of the product is anti-clockwise or clockwise respectively.

iii. Since $\left|\vec{a} \times \vec{b}\right| = \left|\vec{a}\right|\left|\vec{b}\right| \text{Sin}\,\theta$ …… (2)

Which is the area of the parallelogram whose two adjacent sides are $\left|\vec{a}\right|$ and $\left|\vec{b}\right|$.

Hence, area of parallelogram OABC = $\left|\vec{a} \times \vec{b}\right|$

and area of triangle OAB = $\frac{1}{2}\left|\vec{a} \times \vec{b}\right|$

If th vertices of a parallelogram are given, then
area of parallelogram OABC = $\left|\overrightarrow{OA} \times \overrightarrow{OB}\right|$

and, area of triangle OAB = $\frac{1}{2}\left|\overrightarrow{OA} \times \overrightarrow{OB}\right|$

iv.

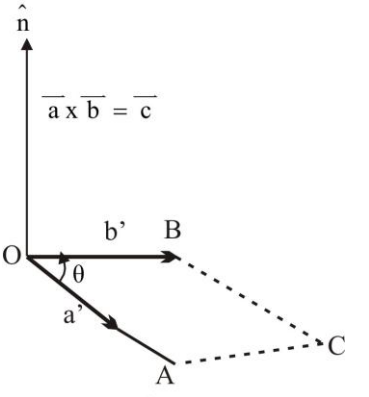

Fig. 20

If n is the unit vector in the directions of $\vec{c} = \vec{a} \times \vec{b}$ then

$$n = \frac{\vec{c}}{|c|} = \frac{\vec{a} \times \vec{b}}{|a \times b|}$$

or $$n = \frac{\vec{a} \times \vec{b}}{|a||b|\text{Sin}\,\theta}$$

from equation (2) we also find.

$$\text{Sin}\,\theta = \frac{\left|\vec{a} \times \vec{b}\right|}{|a||b|}$$

6.13 Rectangular form of $\vec{a} \times \vec{b}$ (Analytical expression of $\vec{a} \times \vec{b}$)

If $\vec{a} = a_1i + a_2j + a_3k$
and $\vec{b} = b_1i + b_2j + b_3k$
then $\vec{a} \times \vec{b} = (a_1i + a_2j + a_3k) \times (b_1i + b_2j + b_3k)$
$= (a_1b_2k - a_1b_3j - a_2b_1k + a_2b_3j + a_3b_1j - a_3b_2j)$
$= (a_2b_3 - a_3b_2)i - (a_1b_3 - a_3b_1)j + (a_1b_2 - a_2b_1)k$
This result can be expressed in determinant form as

$$\overrightarrow{a} \times \overrightarrow{b} = \begin{vmatrix} i & j & k \\ a_1 & a_2 & a_3 \\ b_1 & b_2 & b_3 \end{vmatrix}$$

Example 11:

If $\overrightarrow{a} = 2i + 3j + 4k$ $\overrightarrow{b} = I - j + k$, Find

(i) $\overrightarrow{a} \times \overrightarrow{b}$

(ii) Sine of the angle between these vectors.

(iii) Unit vector perpendicular to each vector.

Solution:

(i) $$\overrightarrow{a} \times \overrightarrow{b} = \begin{vmatrix} i & j & k \\ 2 & 3 & 4 \\ 1 & -1 & 1 \end{vmatrix}$$

$$\overrightarrow{a} \times \overrightarrow{b} = i(3 + 4) - j(2 - 4) + k(-2 - 3)$$
$$= 7i + 2j - 5k$$

(ii) $$\text{Sin } \theta = \frac{\left|\overrightarrow{a} \times \overrightarrow{b}\right|}{\left|\overrightarrow{a}\right|\left|\overrightarrow{b}\right|} = \frac{\sqrt{7^2 + 2^2 + (-5)^2}}{\sqrt{2^2 + 3^2 + 4^2}.\sqrt{1^2 + (-1)^2 + 1^2}}$$

$$= \frac{\sqrt{78}}{\sqrt{29}\sqrt{3}}$$

$$\text{Sin } \theta = \sqrt{\frac{26}{29}}$$

(iii) If $\hat{n}$ is the unit vector perpendicular to $\overrightarrow{a}$ and $\overrightarrow{b}$ then

$$\hat{n} = \frac{\overrightarrow{a} \times \overrightarrow{b}}{\left|\overrightarrow{a} \times \overrightarrow{b}\right|} = \frac{7i + 2j - 5k}{\sqrt{78}}$$

Example 12:

$\overrightarrow{a} = 3i + 2k$, $\overrightarrow{b} = 4i + 4j - 2k$

$\overrightarrow{c} = i - 2j + 3k$, $\overrightarrow{d} = 2i - j + 5k$

Compute $(\overrightarrow{d} \times \overrightarrow{c}).(\overrightarrow{a} - \overrightarrow{b})$

Solution:

$$\overrightarrow{d} \times \overrightarrow{c} = \begin{vmatrix} i & j & k \\ 2 & -1 & 5 \\ 1 & -2 & 3 \end{vmatrix}$$

$$= i(-3 + 10) - j(6 - 5) + k(-4 + 1)$$
$$= 7i - j - 3k$$

Also $\overrightarrow{a} - \overrightarrow{b} = -i - 4j + 4k$

Hence $(\overrightarrow{d} \times \overrightarrow{c}).(\overrightarrow{a} - \overrightarrow{b}) = (7i - j - 3k).(-i - 4j + 4k)$

$= -7 + 4 - 12$

$= -15$

Example 13:

Find the area of the parallelogram with adjacent sides,

$\overrightarrow{a} = i - j + k$, and $\overrightarrow{b} = 2j - 3k$

Solution:

$$\overrightarrow{a} \times \overrightarrow{b} = \begin{vmatrix} i & j & k \\ 1 & -1 & 1 \\ 0 & 2 & -3 \end{vmatrix}$$

$= i(3 - 2) - j(-3 - 0) + k(2 + 0)$

$= i + 3j + 2k$

Area of parallelogram $= |\overrightarrow{a} \times \overrightarrow{b}| = \sqrt{1 + 9 + 4}$

$= \sqrt{14}$ square unit.

Example 14:

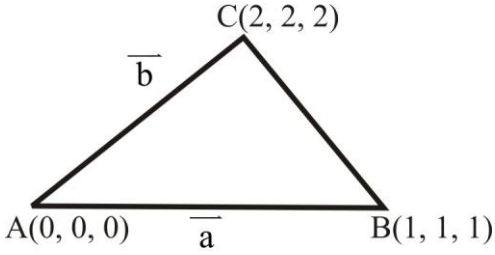

Fig. 21

Find the area of the triangle whose vertices are

A(0, 0, 0), B(1, 1, 1) and C(0, 2, 3)

Solution:

Since $\overrightarrow{AB} = (1 - 0, 1 - 0, 1 - 0)$

$= (1, 1, 1)$

and $\overrightarrow{AC} = (0 - 0, 2 - 0, 3 - 0)$

$\overrightarrow{AC} = (0, 2, 3)$

$$\overrightarrow{AB} \times \overrightarrow{AC} = \begin{vmatrix} i & j & k \\ 1 & 1 & 1 \\ 0 & 2 & 3 \end{vmatrix}$$

$= i(3 - 2) - j(3 - 0) + k(2 - 0)$

$= i - 3j + 2k$

Area of the triangle ABC $= \frac{1}{2} |\overrightarrow{AB} \times \overrightarrow{AC}| = \frac{1}{2}\sqrt{1^2 + (-3)^2 + 2^2}$

$= \frac{\sqrt{14}}{2}$ square unit

Example 15:

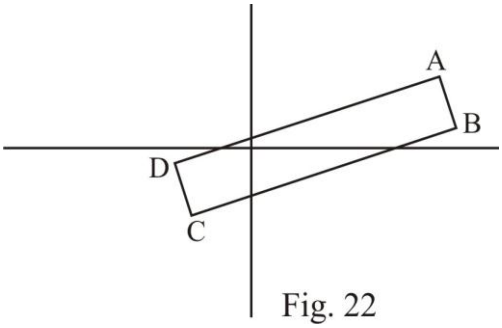

Fig. 22

Prove by the use of cross-product that the points

A(5, 2, −3), B(6, 1, 4), C(−2, −3, 6) and D(−3, −2, −1) are the vertices of a parallelogram.

Solution:

Since $\overrightarrow{AB} = (1, -1, 7)$

$\overrightarrow{DC} = (+1, -1, +7)$

$\overrightarrow{BC} = (-8, -4, 2)$

and $\overrightarrow{AD} = (-8, -4, 2)$

$$\overrightarrow{AB} \times \overrightarrow{DC} = \begin{vmatrix} i & j & k \\ 1 & -1 & 7 \\ 1 & -1 & 7 \end{vmatrix}$$

$$= i(-7-7) - j(+7-7) + k(1-1)$$

$\overrightarrow{AB} \times \overrightarrow{DC} = 0$, so, $\overrightarrow{AB}$ and $\overrightarrow{DC}$ are parallel.

Also $$\overrightarrow{BC} \times \overrightarrow{AD} = \begin{vmatrix} i & j & k \\ -8 & -4 & 2 \\ -8 & -4 & 2 \end{vmatrix}$$

$$= i(0) - j(0) + k(0)$$

$\overrightarrow{BC} \times \overrightarrow{AD} = 0$, so, $\overrightarrow{BC}$ and $\overrightarrow{AD}$ are parallel.

Hence the given points are the vertices of a parallelogram.

Exercise 6.2

Q.1 Find $\overrightarrow{a} \cdot \overrightarrow{b}$ and $\overrightarrow{a} \times \overrightarrow{b}$

(i) $\overrightarrow{a} = 2i + 3j + 4k$ $\quad$ $\overrightarrow{b} = i - j + k$

(ii) $\overrightarrow{a} = i + j + k$ $\quad$ $\overrightarrow{b} = -5i + 2j - 3k$

(iii) $\overrightarrow{a} = -i - j - k$ $\quad$ $\overrightarrow{b} = 2i + j$

Q.2 Show that the vectors $3i - j + 7k$ and $-6i + 3j + 3k$ are at right angle to each other.

Q.3 Find the cosine of the angle between the vectors:

(i) $\overrightarrow{a} = 2i - 8j + 3k$ $\quad$ $\overrightarrow{b} = 4j + 3k$

(ii) $\overrightarrow{a} = i + 2j - k$ $\quad$ $\overrightarrow{b} = -j - 2k$

(iii) $\overrightarrow{a} = 4i + 2j - k$ $\quad$ $\overrightarrow{b} = 2i + 4j - k$

Q.4 If $\overrightarrow{a} = 3i + j - k$, $\overrightarrow{b} = 2i - j + k$ and $\overrightarrow{c} = 5i + 3k$, find $(2\overrightarrow{a} + \overrightarrow{b}) \cdot \overrightarrow{c}$.

Q.5 What is the cosine of the angle between $\overline{P_1P_2}$ and $\overline{P_3P_4}$ If $P_1(2,1,3)$, $P_2(-4, 4, 5)$, $P_3(0, 7, 0)$ and $P_4(-3, 4, -2)$?

Q.6 If $\vec{a} = [a_1, a_2, a_3]$ and $\vec{b} = [b_1, b_2, b_3]$, prove that:

$$\vec{a}.\vec{b} = \frac{1}{2}\left[\left|\vec{a} + \vec{b}\right|^2 - \left|\vec{a}\right|^2 - \left|\vec{b}\right|^2\right]$$

Q.7 Find $(\vec{a} + \vec{b}).(\vec{a} - \vec{b})$ if $\vec{a} = i + 2j + 3k$ and $\vec{b} = 2i - j + k$.

Q.8 Prove that for every pair of vectors $\vec{a}$ and $\vec{b}$

$$(\vec{a} + \vec{b}).(\vec{a} - \vec{b}) = \left|\vec{a}\right|^2 - \left|\vec{b}\right|^2$$

Q.9 Find x so that $\vec{a}$ and $\vec{b}$ are perpendicular,

(i) $\vec{a} = 2i + 4j - 7k$ and $\vec{b} = 2i + 6j + xk$

(ii) $\vec{a} = xi - 2j + 5k$ and $\vec{b} = 2i - j + 3k$

Q.10 If $\vec{a} = 2i - 3j + 4k$ and $\vec{b} = 2j + 4k$

Find the component or projection of $\vec{a}$ along $\vec{b}$.

Q.11 Under what condition does the relation $(\vec{a}.\vec{b})^2 = \vec{a}^2\vec{b}^2$ hold for two vectors $\vec{a}$ and $\vec{b}$.

Q.12 If the vectors 3i + j – k and λ I – 4 j + 4 k are parallel , find value of λ.

Q.13 If $\vec{a} = i - 2j + k$, $\vec{b} = i + 2j - 4k$, $\vec{c} = 2i - 3j + k$ Evaluate:

(i) $(\vec{a} \times \vec{b}).(\vec{a} \times \vec{c})$ (ii) $(\vec{a} \times \vec{b}) \times (\vec{a} \times \vec{c})$

Q.14 If $\vec{a} = i + 3j - 7k$ and $\vec{b} = 5i - 2j + 4k$. Find:

(i) $\vec{a}.\vec{b}$ (ii) $\vec{a} \times \vec{b}$

(iii) Direction cosines of $\vec{a} \times \vec{b}$

Q.15 Prove that for the vectors $\vec{a}$ and $\vec{b}$

(i) $\left|\vec{a} \times \vec{b}\right|^2 + \left|\vec{a}.\vec{b}\right|^2 = \left|\vec{a}\right|^2\left|\vec{b}\right|^2$

(ii) $(\vec{a} - \vec{b}) \times (\vec{a} \times \vec{b}) = 2(\vec{a} \times \vec{b})$

Q.16 Prove that for vectors $\vec{a}$, $\vec{b}$ and $\vec{c}$

$$[\vec{a} \times (\vec{b} + \vec{c})] + [\vec{b} \times (\vec{c} + \vec{a})] + [\vec{c} \times (\vec{a} + \vec{b})] = 0$$

Q.17 Find a vector perpendicular to both the lines AB and CD, where A is (0, 2, 4), B is (3, –1, 2), C is (2, 0, 1) and D is (4, 2, 0).

Q.18 Find $\left|(\vec{a} \times \vec{b}) \times c\right|$ if $\vec{a} = i - 2j - 3k$, $\vec{b} = 2i + j - k$, $\vec{c} = i + 3j - 2k$.

Q.19 Find the sine of the angle and the unit vector perpendicular to each:

(i) $\vec{a} = i + j + k$ and $\vec{b} = 2i + 3j - k$

(ii) $\vec{a} = 2i - j + k$ and $\vec{b} = 3i + 4j - k$

Q.20 Given $\vec{a} = 2i - j$ and $\vec{b} = j + k$, if $\left|\vec{c}\right| = 12$ and $\vec{c}$ is perpendicular to both $\vec{a}$ and $\vec{b}$, write the component form of $\vec{c}$.

Q.21 Using cross product, find the area of each triangle whose vertices have the following co-ordinates:

(i) (0, 0, 0),(1, 1, 1),(0, 0, 3)

(ii) (2, 0, 0), (0, 2, 0), (0, 0, 2)

(iii) (1, -1, 1),(2, 2, 2), (4, -2, 1)

Q.22 Find the area of parallelogram determined by the vectors $\vec{a}$ and $\vec{b}$ $\vec{a} = i + 2j + 3k$ and $\vec{b} = -3i - 2j + k$.

Answers 6.2

Q.1 **(i)** 3; 7i – 2j – 5k **(ii)** –6, –5i – 2i + 7k **(iii)** –3; –i –2j + k

Q.3 **(i)** $-\frac{33}{5\sqrt{77}}$ **(ii)** 0 **(iii)** $\frac{17}{21}$ **Q.4** 37

Q.5 $\frac{5}{7\sqrt{22}}$ **Q.7** 8 **Q.9(i)**4 **(ii)** $-\frac{17}{2}$ **Q.10** $\sqrt{5}$

Q.11 [0, 11] **Q.12** $\lambda = -12$ **Q.13** (i) 15 (ii)i – 2j + k

Q.14 **(i)** –29 **(ii)** –2i – 39j – 17k **(iii)** $-\frac{2}{\sqrt{1814}}, \frac{-39}{\sqrt{1814}}, \frac{-17}{\sqrt{1814}}$

Q.17 7i – j + 12k **Q.18** $5\sqrt{26}$

Q.19 **(i)** $\sqrt{\frac{13}{21}}, \frac{-4i + 3j + k}{\sqrt{26}}$ **(ii)** $\sqrt{\frac{155}{156}}, \frac{-3i + 5j + 11k}{\sqrt{155}}$

Q.20 –4i – 8j + 8k

Q.21 **(i)** $\frac{3\sqrt{2}}{2}$ sq. unit. **(ii)** $2\sqrt{3}$ sq. unit.

(iii) $\frac{\sqrt{110}}{2}$ sq. unit. Q.22 $\sqrt{180}$ sq. unit

Summary

A vector is a quantity which has magnitude as well as direction while scalar is a quantity which has only magnitude. Vector is denoted as $\overrightarrow{AB}$ or $\overrightarrow{OP}$.

1. If P (x, y, z) be a point in space, then the position vector of P relative to 0 = $\overrightarrow{OP}$.
2. Unit coordinator vectors x, j, k are taken as unit vector s along axis $\overrightarrow{OP}$ = xi + yj + zk.
3. Magnitude of a vector. i.e. $|\overrightarrow{OP}| = \sqrt{x^2 + y^2 + z^2}$
4. Unit vector of a (non-zero vector), then $\hat{a} = \dfrac{\overrightarrow{a}}{|a|}$
5. Direction cosines of $\overrightarrow{OP}$ = xi + yj + zk then,

$$\cos\alpha = \frac{x}{|\overrightarrow{OP}|}.\ \text{Cos}\beta = \frac{y}{|\overrightarrow{OP}|}.\text{Cos}\gamma = \frac{z}{|\overrightarrow{OP}|}$$

Scalar product:

The scalar product of two vector $\overrightarrow{a}$ and $\overrightarrow{b}$ is defined as $\overrightarrow{a}\ .\ \overrightarrow{b} = |\overrightarrow{a}||\overrightarrow{b}|\ \text{Cos}\,\theta$

1. If a.b = 0, vectors are perpendicular.
2. i.j = j.k = i.k = zero while i.i = j.j = k.k = 1
3. $\overrightarrow{a}\ .\ \overrightarrow{b} = (a_1i + a_2j + a_3k).(b_1i + b_2j + b_3k) = a_1b_1 + a_2b_2 + a_3b_3$

Vector product:

The vector or cross product of two vectors $\overrightarrow{a}$ and $\overrightarrow{b}$ denoted $\overrightarrow{a}\ x\ \overrightarrow{b}$ and is defined as: $\overrightarrow{a}\ x\ \overrightarrow{b} = |\overrightarrow{a}||\overrightarrow{b}|\ \text{Sin}\,\theta\ n$, $\text{Sin}\,\theta = \dfrac{|a\ x\ b|}{|a||b|}$

1. $n = \dfrac{\overrightarrow{a}\ x\ \overrightarrow{b}}{|a\ x\ b|}$ unit vector.
2. $\overrightarrow{a}\ x\ \overrightarrow{b} = 0$. $\overrightarrow{a}$ and $\overrightarrow{b}$ are parallel or collinear.
3. i x j = j x j = k x k = 0 and i x j = k.j x k = i, k x i = j
4. $\overrightarrow{a}\ x\ \overrightarrow{b} = -\overrightarrow{b}\ x\ \overrightarrow{a}$
5. $\overrightarrow{a}\ x\ \overrightarrow{b} = (a_1i + a_2j + a_3k)\ x\ (b_1i + b_2j + b_3k)$

$$= \begin{vmatrix} i & j & k \\ a_1 & a_2 & a_3 \\ b_1 & b_2 & b_3 \end{vmatrix}$$

Short Questions

Write the short answers of the following:

Q.1: What is scalar? Give examples.
Q.2: What is a vector? Give example.
Q.3: What is unit vector?
Q.4: Find the formula for magnitude of the vector $\vec{r} = xi + yj + zk$

Q.5: Find the magnitude of vector $-2i - 4j + 3k$

Q.6: What are parallel vectors?
Q.7: Find α, so that $|\alpha i + (\alpha + 1)j + 2k| = 3$
Q.8: If cosα , cosβ , cosγ are direction cosines of a vector

$\vec{r} = xi + yj + zk$, then show that $\cos^2\alpha + \cos^2\beta + co^2\gamma = 1$

Q.9: Find the unit vector along vector $4i - 3j - 5k$.

Q.10: Find the unit vector parallel to the sum of the vectors

$\bar{a} = [2, 4, -5]$, $\vec{b} = [1, 2, 3]$

Q.11: Given the vectors, $\bar{a} = 3i - 2j + k$, $\bar{b} = 2i - 4j - 3k$

$\bar{c} = -i + 2j + 2k$, Find a +b + c

Q.12: Given the vectors $\bar{a} = 3i + j - k$ and $\bar{b} = 2i + j - k$,find magnitude

of $3\bar{a} - \bar{b}$

Q.13: Find a vector whose magnitude is 2 and is parallel to $5i + 3j + 2k$.

Q.14: Define scalar product of two vectors.

Q.15 Find $\bar{a}.\bar{b}$ if $\bar{a} = i + 2j + 2k$, $\bar{b} = 3i - 2j - 4k$

Q.16: Find (a +b) . (a – b) if

$\bar{a} = 2i + 2j + 3k$, $\bar{b} = 2i - j + k$

Q.17: Define Vector product.

Q.18: If $\bar{a} = 2i + 3j + 4k$, $\bar{b} = i - j + k$

Find $|\vec{a} \times \vec{b}|$

Q.19: Find the area of parallelogram with adjacent sides,

$\bar{a} = 7i - j + k$ and $\bar{b} = 2j - 3k$

Q.20: For what value of λ, the vectors $2i - j + 2k$ and $3i + 2\lambda j$ are perpendicular.

Q.21: Under what conditions does the relation $\bar{a} \cdot \bar{b} = |\bar{a}|\,|\bar{b}|$ hold?

Q.22: Find scalars x and y such that $x(i + 2j) + y(3i + 4j) = 7$

Q.23: Prove that if $\bar{a} = i + 3j - 2k$ and $\bar{b} = i - j - k$, then $\bar{a}$ and $\bar{b}$ are perpendicular to each other.

Answers

5. $\sqrt{29}$

7. 1 , – 2

9. $\frac{4i - 3j - 5k}{5\sqrt{2}}$

10. $\frac{3i + 6j - 2k}{7}$

11. $4i - 4j + 0k$

12. $\sqrt{54}$

13. $\frac{10i + 6j + 4k}{\sqrt{38}}$

15. –9

16. 8

18. $\sqrt{78}$

19. $\sqrt{14}$ sq. unit

20. $\lambda = 3$

21 $\theta = 0^{o}$

22. $x = \frac{-1}{2}$, $y = 5/2$

Objective Type Question

Q.1 Each questions has four possible answers. Choose the correct answer and encircle it.

__1. Magnitude of the vector 2i – 2j – k is:
(a) 4 (b) 3 (c) 2 (d) 1

__2. Unit vector of i + j + k is:
(a) i + j + k (b) $\frac{1}{3}$(i + j + k)
(c) $\frac{1}{\sqrt{3}}$(i + j + k) (d) $\frac{1}{2}$ (i + j + k)

__3. Unit vector of i – 2j – 2k is:
(a) i – 2j – 2k (b) $\frac{1}{3}$(i – 2j – 2k)
(c) $\frac{1}{\sqrt{3}}$(i – 2j – 2k) (d) $\frac{1}{2}$ (i – 2j – 2k)

__4. If $\hat{i}$, $\hat{j}$ and k are orthogonal unit vectors, then j x i is:
(a) k (b) $-k$ (c) 1 (d) -1

__5. The magnitude of a vector $\hat{i}-3\hat{j}+5k$ is:
(a) 3 (b) 25 (c) 35 (d) $\sqrt{35}$

__6. In *l*, m and n are direction cosine of a vector, then:
(a) $l^2-m^2-n^2=1$ (b) $l^2-m^2+n^2=1$
(c) $l^2+m^2-n^2=1$ (d) $l^2+m^2+n^2=1$

__7. If θ is the angle between the vector $\vec{a}$ and $\vec{b}$, then cos θ is:
(a) $\vec{a}\cdot\vec{b}$ (b) $\frac{\vec{a}\cdot\vec{b}}{|\vec{a}||\vec{b}|}$
(c) $\frac{\vec{a}\cdot\vec{b}}{|\vec{a}|}$ (d) $\frac{\vec{a}\cdot\vec{b}}{|\vec{b}|}$

__8. If $\vec{a}$ = $a_1j + a_2j + a_3k$, $\vec{b}$ = $b_1i + b_2j + b_3k$, then $\vec{a}\cdot\vec{b}$ is:
(a) $a_1b_1j + a_2b_2j + a_3b_3k$ (b) $a_1b_1 + a_2b_2 + a_3b_3$
(c) $a_1b_2j + a_2b_3j + a_3b_1k$ (d) None of these

__9. $\vec{a}\cdot\vec{b}=0$ implies that $\vec{a}$ and $\vec{b}$ are:
(a) Perpendicular (b) Parallel

(c) Non-parallel (d) Oblique

__10. If $\vec{a} = i + j + k$ and $\vec{b} = -i - j - mk$ are perndicular then m will be equal to:
(a) 1 (b) -2 (c) ± 1 (d) ± 3

__11. $\vec{a} \cdot \vec{b}$ is a:
(a) Vector quantity (b) Scalar quantity
(c) Unity (d) None of these

__12. $\vec{a} \cdot \vec{a}$ is equal to:
(a) 1 (b) a^2 (c) $|\vec{a}|$ (d) None of these

__13. If $\vec{a} = 2i - 3j + k$ and $\vec{b} = -i + 2j + 7k$ then $\vec{a} \cdot \vec{b}$ is equal to:
(a) -1 (b) -2 (c) -3 (d) -4

__14. If $\vec{a} \times \vec{b} = 0$ then $\vec{a}$ and $\vec{b}$ is:
(a) Non-parallel (b) Parallel
(c) Perpendicular (d) None of these

__15. The cross product of two vectors $\vec{a}$ and $\vec{b}$ is:
(a) $|\vec{a}||\vec{b}|\cos\theta$ (b) $|\vec{a}||\vec{b}|\sin\theta$
(c) $|\vec{a}||\vec{b}|\sin\theta\,\hat{n}$ (d) $|\vec{a}||\vec{b}|\cos\theta\,\hat{n}$

__16. If $\hat{n}$ is the unit vector in the direction of $\vec{a} \times \vec{b}$, then $\hat{n}$ is:
(a) $\dfrac{\vec{a} \times \vec{b}}{|\vec{a}||\vec{b}|}$ (b) $\dfrac{\vec{a} \cdot \vec{b}}{|\vec{a}||\vec{b}|}$ (c) $\dfrac{|\vec{a} \times \vec{b}|}{|\vec{a}||\vec{b}|\sin\theta}$ (d) $\dfrac{\vec{a} \times \vec{b}}{|\vec{a} \times \vec{b}|}$

__17. $|\vec{a} \times \vec{b}|$ is area of the figure called:
(a) Triangle (b) Rectangle (c) Parallelogram (d) Sector

__18. $\vec{a} \times \vec{b}$ is equal to:
(a) $-\vec{b} \times \vec{a}$ (b) $\vec{b} \times \vec{a}$ (c) $|\vec{a} \times \vec{b}|$ (d) $|\vec{b} \times \vec{a}|$

__19. If $\vec{a}$ and $\vec{b}$ are collinear vectors, then:
(a) $\vec{a} \times \vec{b} = 0$ (b) $\vec{a} \cdot \vec{b} = 0$
(c) $\vec{a} - \vec{b} = 0$ (d) $\vec{a} + \vec{b} = 0$

__20. $|\vec{a} \times \vec{b}|$ is a:
(a) Vector quantity (b) Scalar quantity
(c) Unity (d) None of these

Answers

1.	b	2.	c	3.	b	4.	b	5.	d
6.	d	7.	b	8.	b	9.	a	10.	c
11.	b	12.	b	13.	a	14.	b	15.	c
16.	d	17.	c	18.	a	19.	a	20.	b