Remember to bring this along to your lab!

CS2100 Computer Organisation
Lab #10: Using Logisim II
(Week 13: 12 – 16 April 2021)

[This document is available on LumiNUS and module website http://www.comp.nus.edu.sg/~cs2100]

Name: _____ Student No.: _____

Lab Group: _____

Objective:
In this experiment, you will use **Logisim** to analyse and design sequential circuits.

Part I

1.

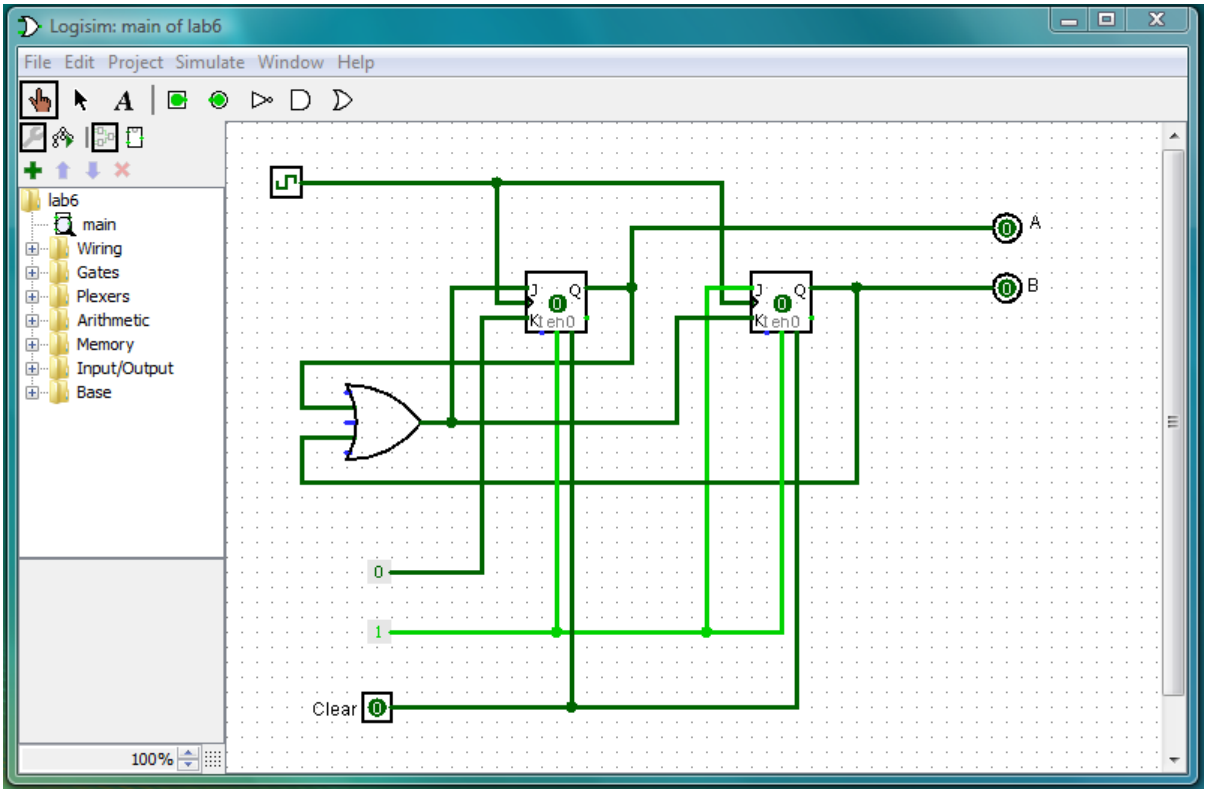

Run Logisim, open the file **lab10part1.circ**. The circuit is shown below.

2. The circuit consists of two JK flip-flop and an OR gate. Note the following:
   - The outputs of the two JK flip-flops are labelled *A* and *B*, which form the state of the circuit.
   - The Clock is connected to the clock inputs of the flip-flops.
   - The logic constant 1 is connected to the Enable inputs of the flip-flops.
   - The Clear switch is connected to the clear inputs of the flip-flops. Hence when Clear = 1, it clears the contents of both flip-flips to 0, bringing the circuit to the initial state of *AB*=00.
   - The flip-flop inputs are as follows:

For flip-flop *A*: $\boldsymbol{JA = A + B}$; $\boldsymbol{KA = 0}$

For flip-flop *B*: $\boldsymbol{JB = 1}$; $\boldsymbol{KB = A + B}$

3. Complete the following table: [6 marks]

Present state		Flip-flop inputs				Next state	
A	***B***	***JA***	***KA***	***JB***	***KB***	A^+	B^+
0	0						
0	1						
1	0						
1	1						

4. Verify the correctness of your table above by testing the circuit in Logisim.
   a) Click on "Clear" input to get 1. This clears both flip-flops to 0, bringing the circuit to the initial state of *AB*=00.
   b) Click on "Clear" input to get 0 before you proceed. This puts the flip-flops in their normal operation mode.
   c) Clicking the "Clock" input toggles its value. When the "Clock" value changes from 0 to 1 (i.e. a rising edge), the flip-flops react according to the commands at their J and K inputs.
   d) Click the "Clock" input several times to simulate the square wave, and watch the outputs of the flip-flops change their values. Do the values follow your table above?
   e) If at any point of time you want to reset the flip-flops to the initial state of 00, go to step (a) above.

5.

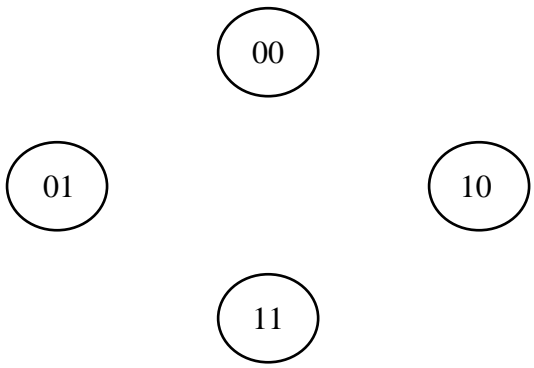

Complete the state diagram below. [4 marks]

Part II

6. You will design a sequential circuit using JK flip-flops. The flip-flop inputs are given below:

   For flip-flop *A*: $\boldsymbol{JA = 1}$; $\boldsymbol{KA = A \cdot B}$

   For flip-flop *B*: $\boldsymbol{JB = 0}$; $\boldsymbol{KB = (A \cdot B)'}$

7. Complete the following table: [6 marks]

Present state		Flip-flop inputs				Next state	
A	***B***	***JA***	***KA***	***JB***	***KB***	A^+	B^+
0	0						
0	1						
1	0						
1	1						

8.

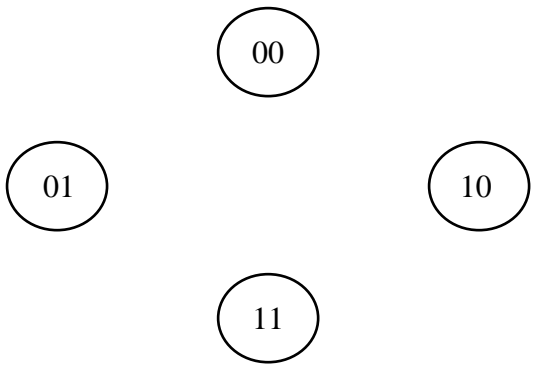

Complete the state diagram below. [4 marks]

9. Implement the circuit on Logisim and show it to your lab TA. In your circuit, you should also include a "Preset" input so that you can set both flip-flops to 1. [5 marks]

10. As this is your final lab, your lab report will not be returned to you.

Total: 25 marks