Assignment #3

Camilo Ortiz
CS 303
12/5/22

Question 3) draw an expression tree corresponding to each of the following

a)

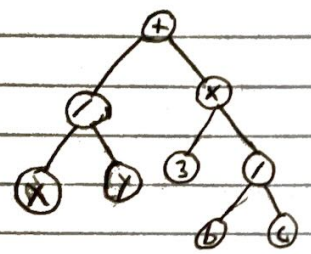

Inorder traversal is : x/y + 3 * b / c

b)

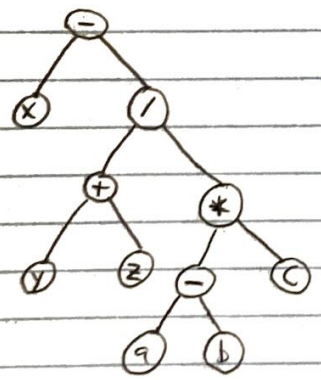

xyz+ab-c*/-

c)

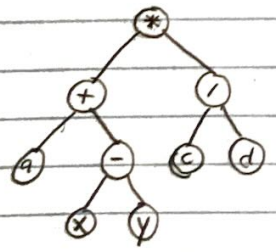

*+a-xy/cd

4)

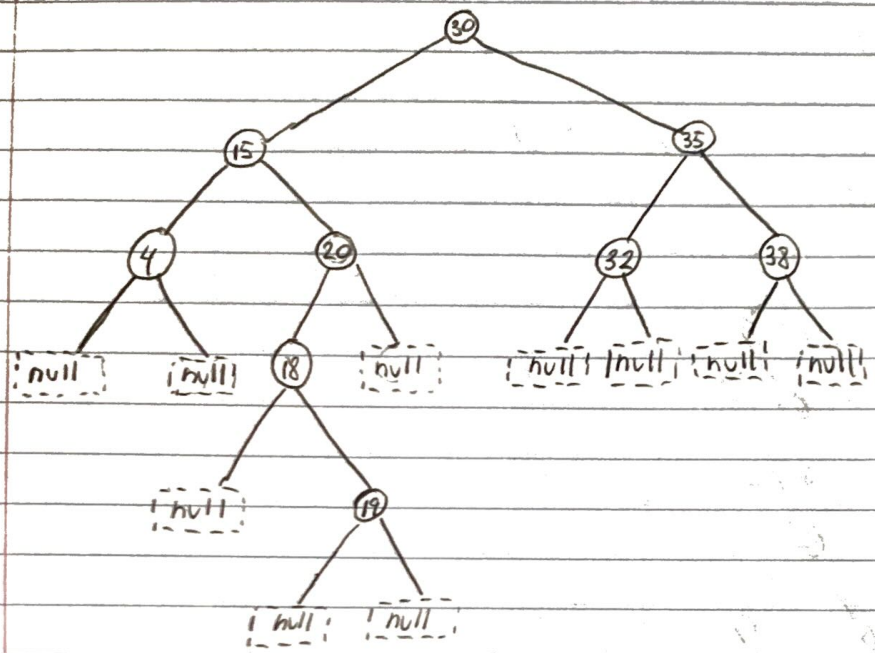
30
15
35
4
20
32
38
null
null
18
null
null
null
null
null
null
19
null
null