1)

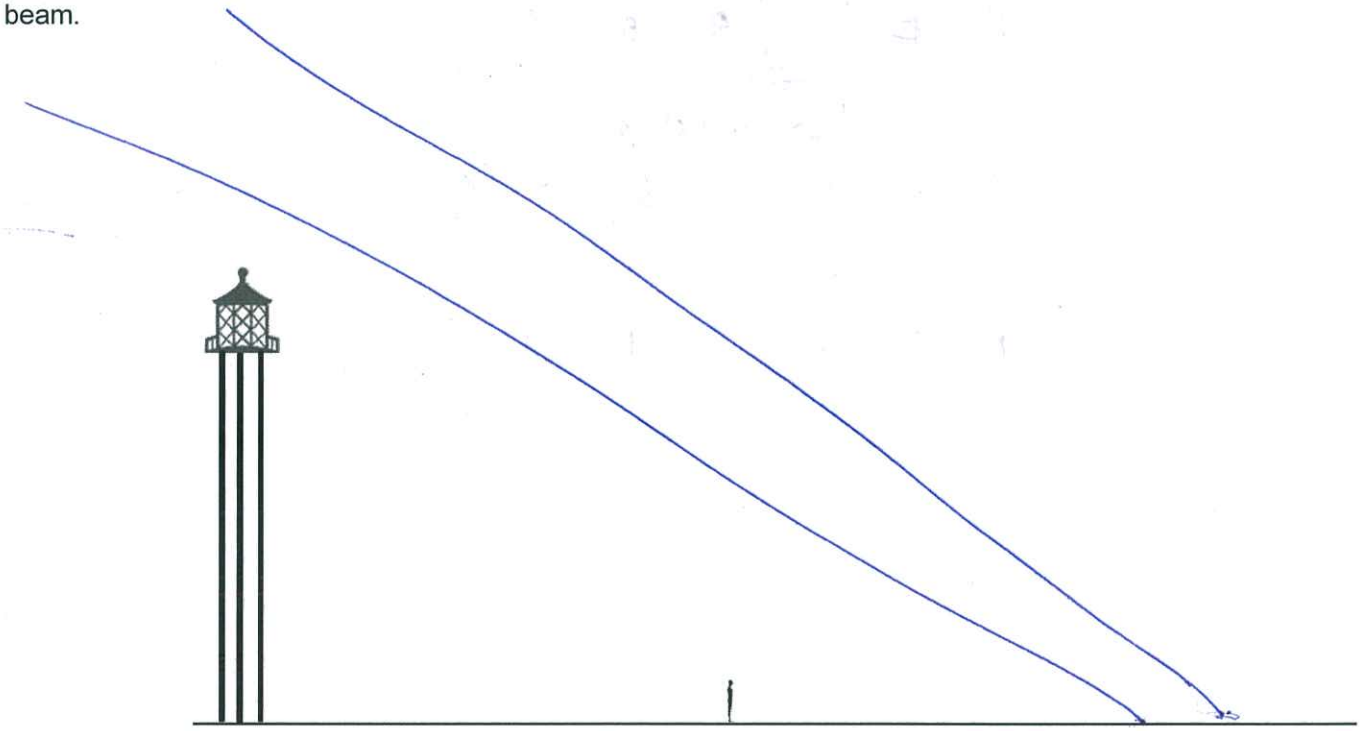

Please sketch the shape of the beam as it appears to you. Your sketch should include two lines – one will show the top part of the beam and the other will show the bottom part of the beam.

1)

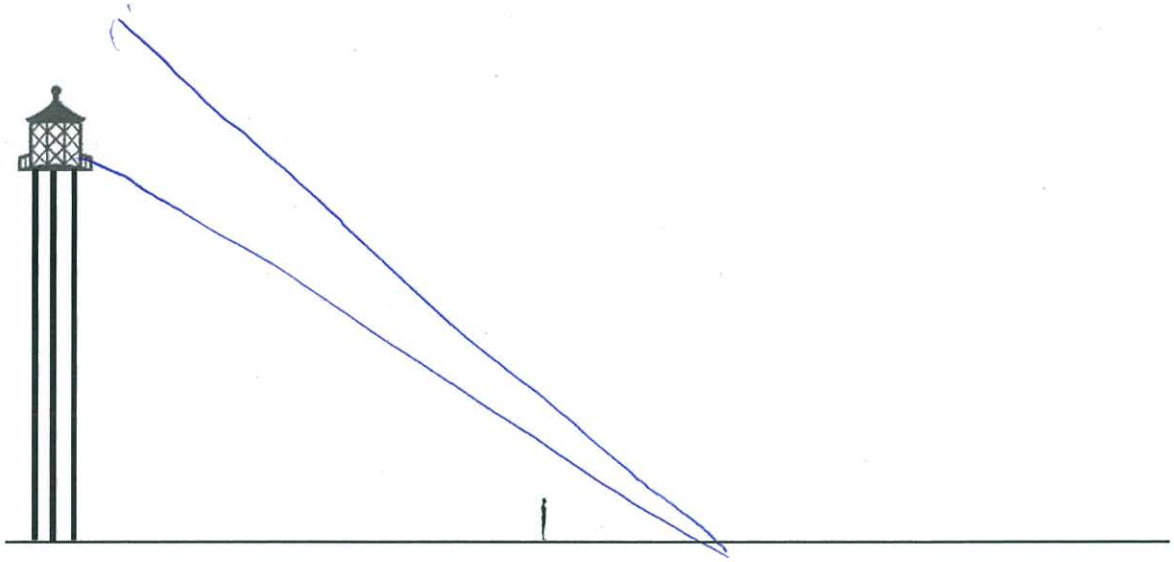

Please sketch the shape of the beam as it appears to you. Your sketch should include two lines – one will show the top part of the beam and the other will show the bottom part of the beam.

1)

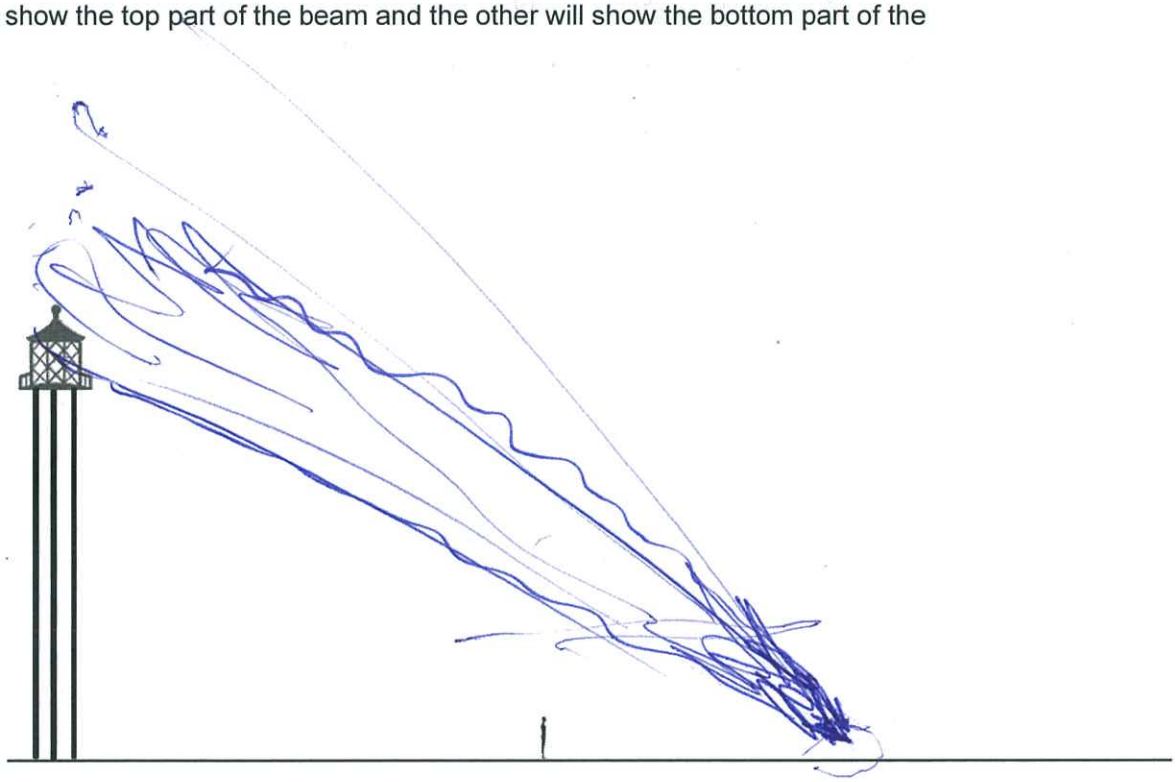

Please sketch the shape of the beam as it appears to you. Your sketch should include two lines – one will show the top part of the beam and the other will show the bottom part of the beam.

(lower version crossed out)

1)

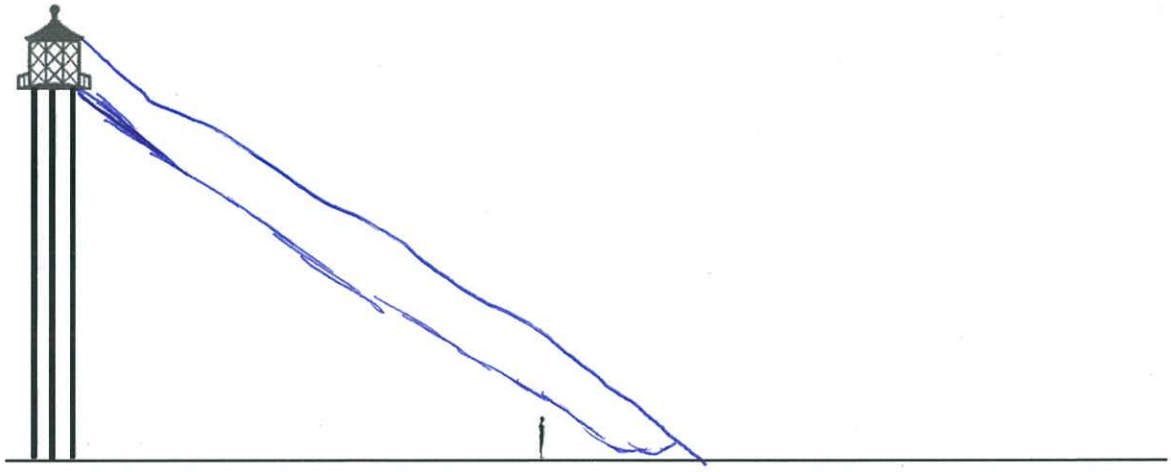

Please sketch the shape of the beam as it appears to you. Your sketch should include two lines – one will show the top part of the beam and the other will show the bottom part of the beam.

1)

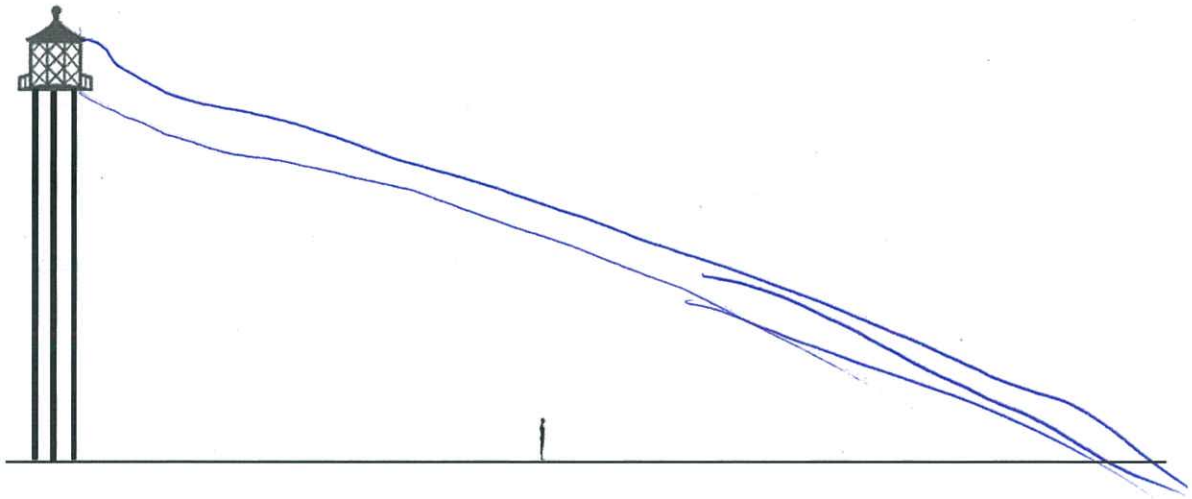

Please sketch the shape of the beam as it appears to you. Your sketch should include two lines – one will show the top part of the beam and the other will show the bottom part of the beam.

No energy to talk about he acted so.

1)

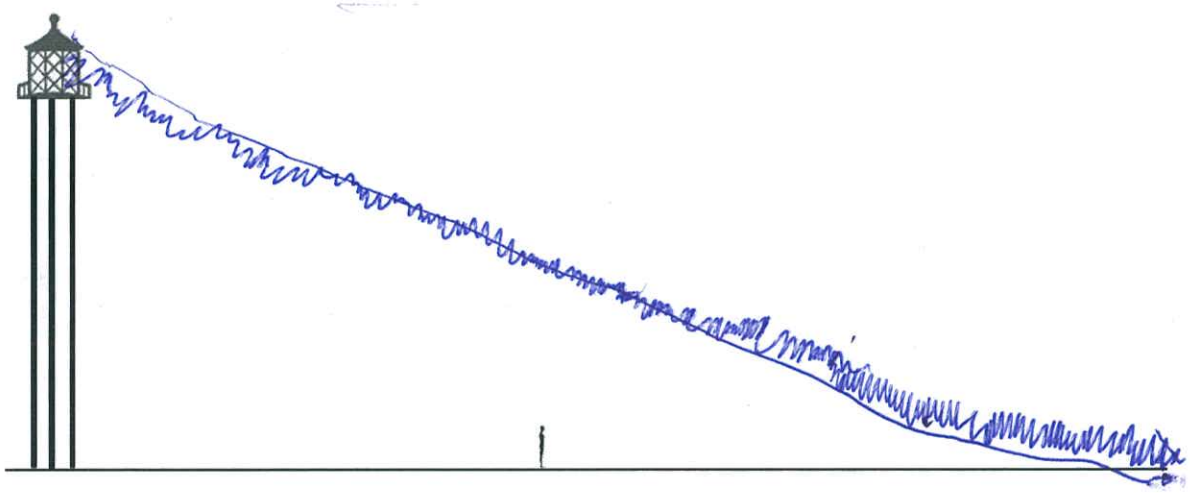

Please sketch the shape of the beam as it appears to you. Your sketch should include two lines – one will show the top part of the beam and the other will show the bottom part of the beam.

1)

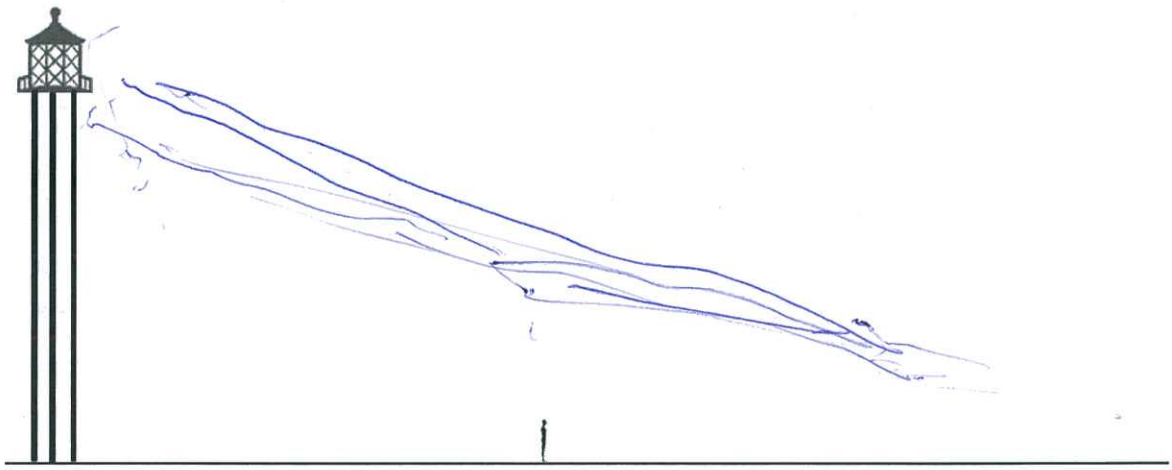

Please sketch the shape of the beam as it appears to you. Your sketch should include two lines – one will show the top part of the beam and the other will show the bottom part of the beam.

1)

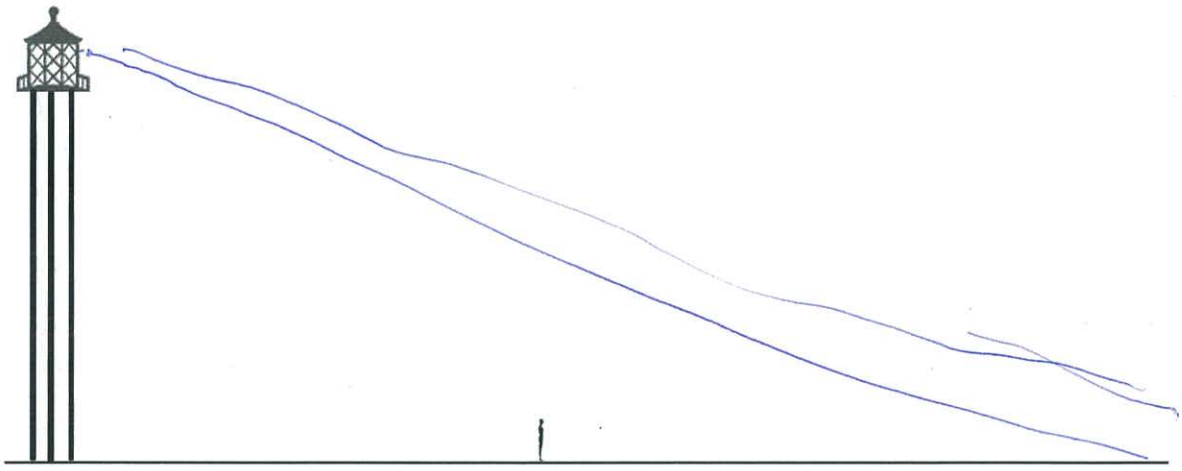

Please sketch the shape of the beam as it appears to you. Your sketch should include two lines – one will show the top part of the beam and the other will show the bottom part of the beam.