| Written Description | Draw and label the base. Draw the bottom of one of the slices. | Draw one slice and label its dimensions. | Write the integral for the volume. |
|---|---|---|---|
| The base is a circle of radius 2 centered about the origin. The cross sections perpendicular to the $x$-axis are squares. | 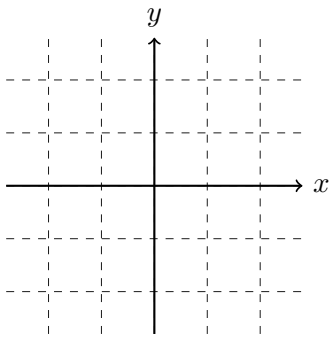  | | |
| The base is a circle of radius 2 centered about the origin. The cross sections perpendicular to the $x$-axis are equilateral triangles. | 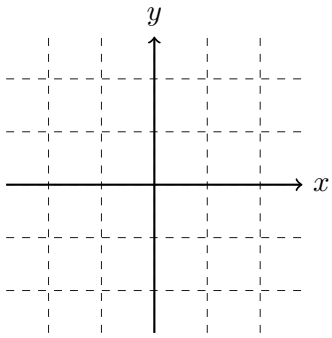  | | |
| The base is a square with vertices at the points $(-2,-2)$, $(-2,2)$, $(2,-2)$, and $(2,2)$. The cross sections are rectangles of height $f(x) = -x^2 + 4$ and are perpendicular to the $x$-axis. | 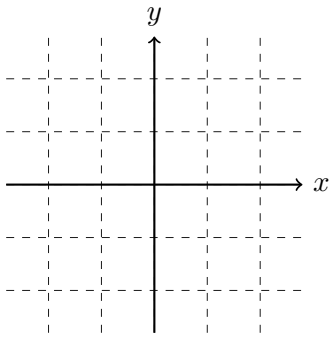  | | |
| The base is the region enclosed by $y = x^2$ and $y = 3$. The cross sections perpendicular to the $y$-axis are squares. | 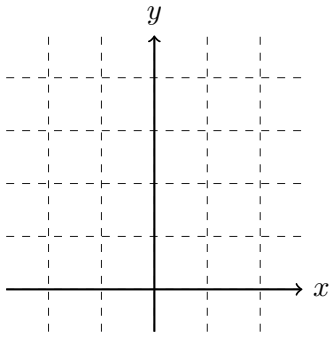  | | |
| The base is the parabolic region $x = y^2$ and $x = 3$. The cross sections perpendicular to the $x$-axis are right isosceles triangles whose leg lies in the region. | 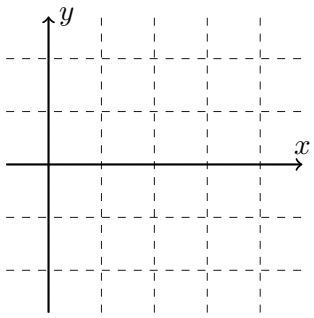  | | |