CLASS –U.K.G

HOME ASSIGNMENT (2025-26)

Thinking Skills

1. Give your child the opportunity to think.
2. Encourage your child to make simple comparison between big/ small.
3. Show your child four objects in a try. Remove or add one object. Ask your child to think what is missing or extra.

General Knowledge:

1. Children should know their telephone no. and home address.
2. Learn Gayatri Mantra.
3. Learn the names of your grand parents.

Let's be Creative:

1. Make 1 stick puppet of any fruit or vegetable.
2. Make two flash cards of letters--------- of size12 cm x 10 cm with pictures.
3. Do practice of writing alphabet.

Language Development

Children have amazing capacity to learn new words, grasp and correlate stories with real life situation.

Encourage them to speak key words like THANK YOU, PLEASE, EXCUSE ME, SORRY. Teach and encourage children to speak short sentences.

Examples.

1. Give me more.
2. I am hungry.
3. Please give me water.
4. I want to play.
5. Please help me.

SUB-ENGLISH

Q.1 Look at the pictures and write (a / an):

a) This is _____ mango. 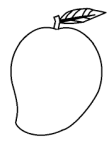

b) Ram has _____ball. 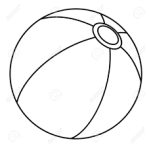

c) That is _____cat. 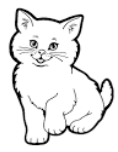

Q.2 Write the names of body parts:

_____ _____ _____

Q.3 Reading Comprehension:

Ben has a new kite. His kite is big and yellow. He will fly his kite at the playground.

a) Who has a new kite? _____.
b) The kite is _____ and _____.
c) Where will Ben fly his kite?

at the zoo. ☐

at the playground. ☐

at the store. ☐

Q.4 Complete the spellings:

m____n b ____s p ____t k___y

Q.5 Cross the odd one out:

a) red wed bed fat

b) fit bit bug pit

c) bun sun gun pen

Q.6 Look at the pictures and write their names:

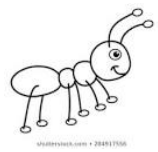 _____ 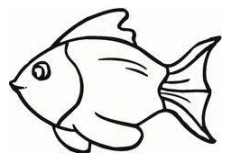 _____ 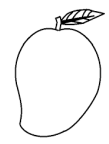 _____

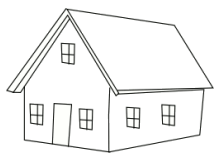 _____ 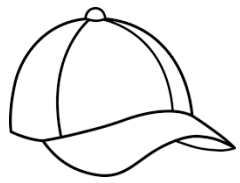 _____ 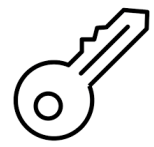 _____

Q.7 Write the opposite for the following words:

day _____ empty _____

Q.9 Match the rhyming words:

red	top
fan	wed
dog	man
hop	log

Q.10 See the objects and write their names:

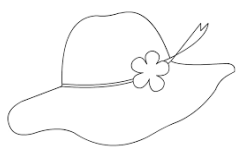

1. This is a _____

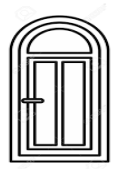

2. This is a _____.

Q.11 Draw the pictures of the opposite words given in the boxes.

Eg.Draw a small ball			
Big ball	Happy face	Day	Fat boy

SUB-MATHS

Q.1 Count and write:

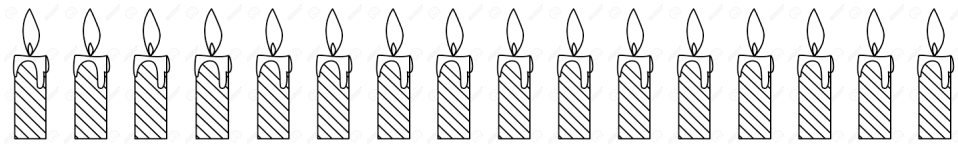

= ☐

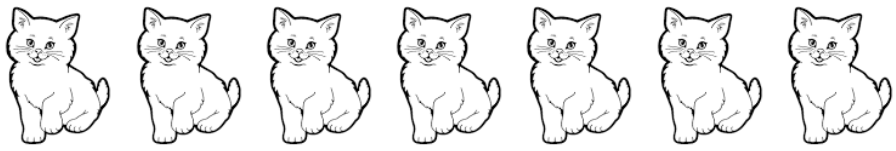

= ☐

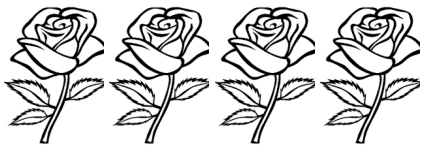

= ☐

Q.2 After/Before /Between:

56 ☐ 78 ☐ 90 ☐

43 ☐ 45 34 ☐ 69 ☐ 71

Q.3 Match the number names with the numerals:

6	four
11	thirteen
13	six
4	eleven

Q.7

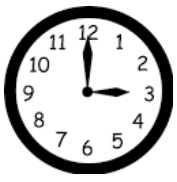

Match the shape to the corresponding pictures:

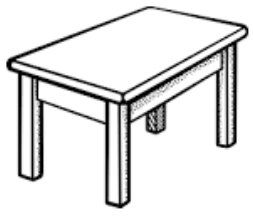

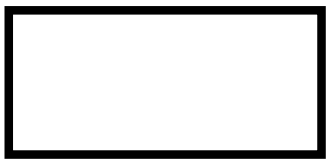

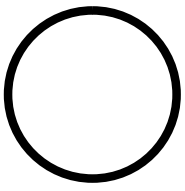

Q.8 Circle the smallest number:

33	**47**	**69**	**23**
98	**65**	**23**	**75**

Q.9 Complete the series:

30				26				22	
10			7			4			

Q.10Write the number names:

14 _____ 12 _____ 11_____

Q.11 Put the sign of > / < or = :

34 ( ) 67 59 ( ) 59

45 ( ) 99 89 ( ) 69

88 ( ) 66 45 ( ) 45

Q.12Paste any two pictures of objects those are similar under the given shape:

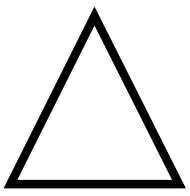	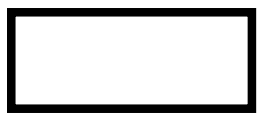	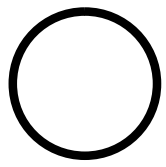	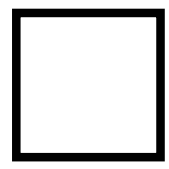

SUB-HINDI

प्र01 सही वर्ण छाँटकर खाली स्थान मे भरिए ।

ग ___ दन	(र / स)	कट ___ ल	(ह / म)
तर ___ श	(क / ज)	___ लजम	(श / र)
क ___ रत	(स / न)	ज ___ मग	(ब / ग)

प्र02 चित्र पहचानकर सही शब्द कर गोला करो ।

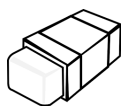

रबड़ कलश

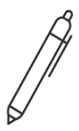

कमल कलम

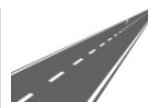

बतख सड़क

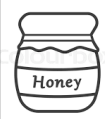

शहद शहर

प्र03 चित्रों की सहायता से वाक्य पूरे कीजिए ।

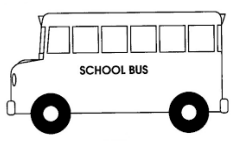

_____ पर चढ़ ।

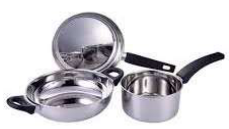

_____ मत पटक ।

अब 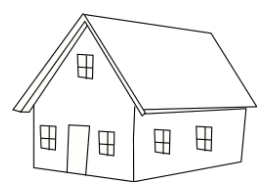 _____ चल ।

गनपत 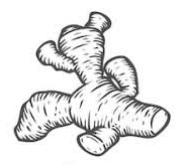 _____ इधर रख ।

प्र04 गोले मे दिए गए वर्ण की सहायता से अधूरे शब्दों को पूरा कीजिए ।

अनब		_____	कटह		_____
उलझ	(न)	_____	मखम	(ल)	_____
उपव		_____	खटम		_____

प्र05 चित्र पहचानकर नाम लिखिए।

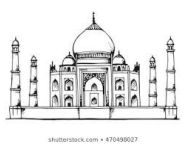

_____

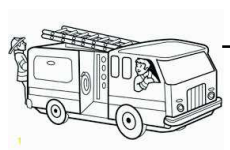

_____

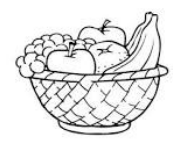

_____

प्र06 गदयांश ।

अमन घर चल कर पढ़ । बस पर मत चढ़ । मटर चख कर रख । अब बस कर। लड़ मत। जल भर कर रख ।

अमन _____ चल ।

बस _____ मत चढ़ ।

_____ भर कर रख ।

समानतुक वाले शब्दों का मिलान कीजिए ।

चढ़	चल
भर	पढ़
जल	कर

प्र07 वाक्य बनाइए।

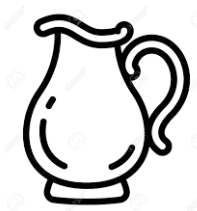

_____

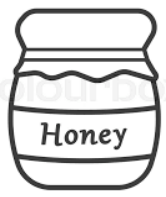

_____

प्र08 चित्रों को उनके नाम से मिलाइए।

अदरक

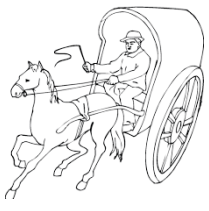

टमटम

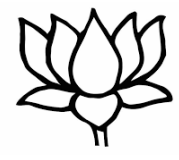

कमल

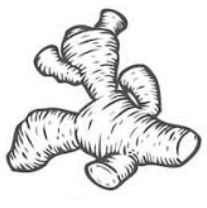

FRUITS

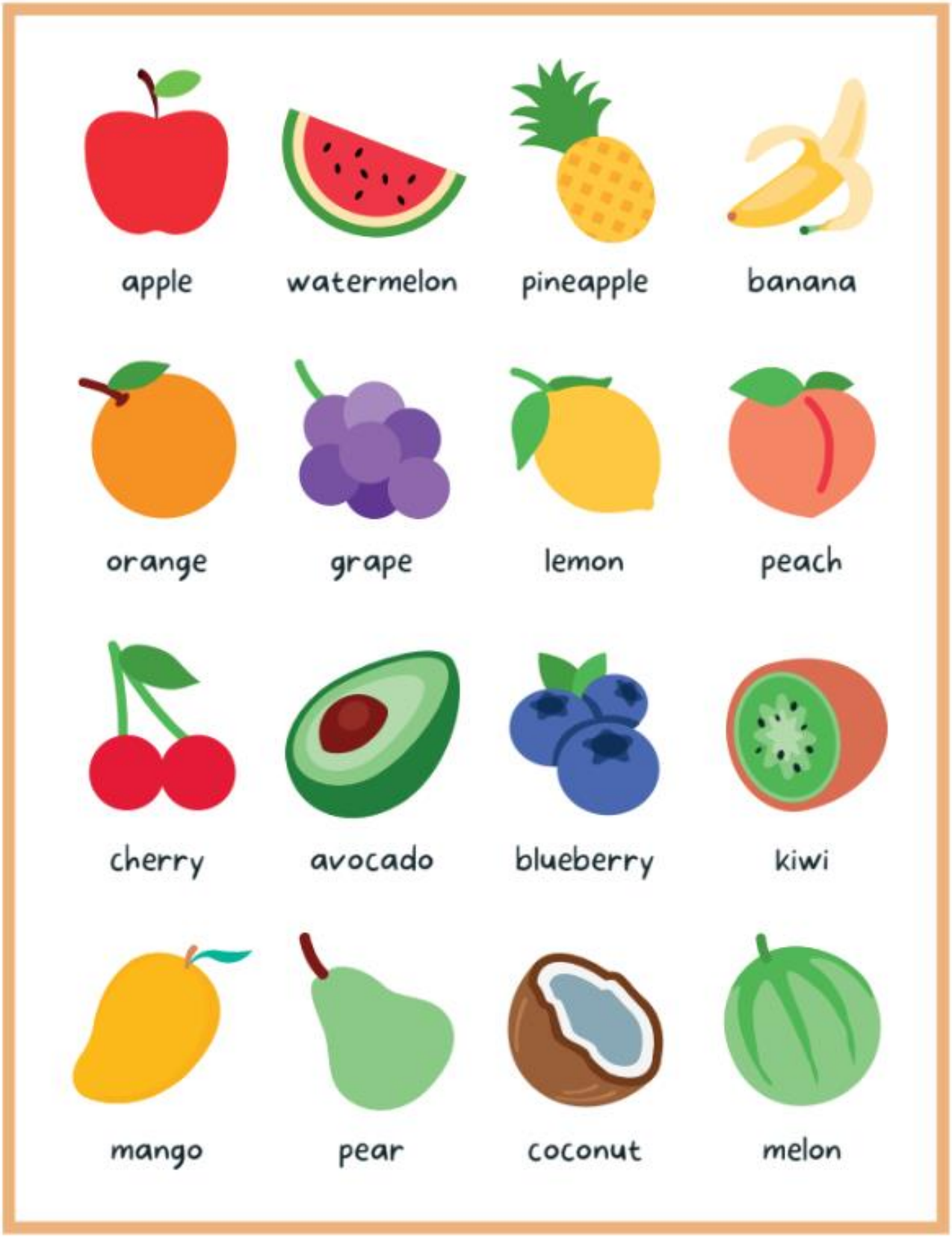
apple
watermelon
pineapple
banana
orange
grape
lemon
peach
cherry
avocado
blueberry
kiwi
mango
pear
coconut
melon

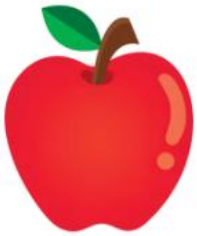

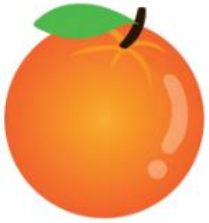

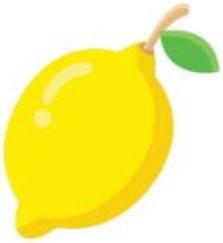

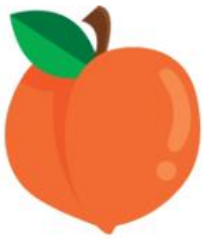

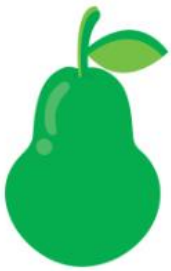

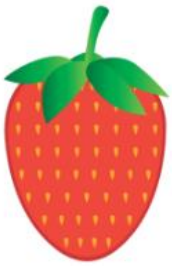

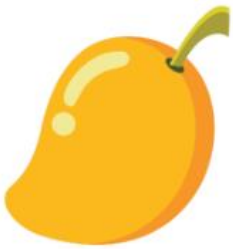

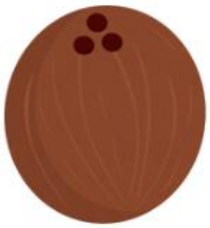

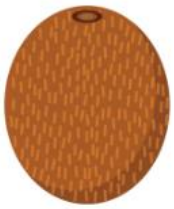

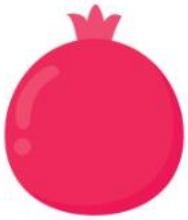

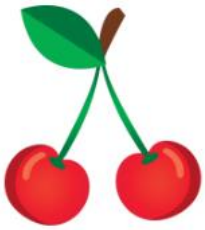

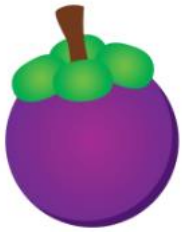

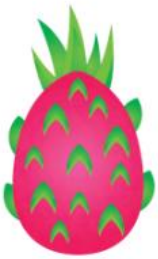

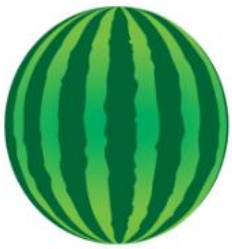

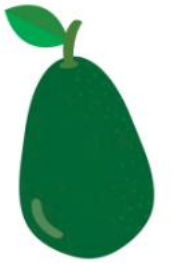

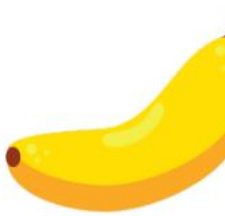

COUNTING FRUITS

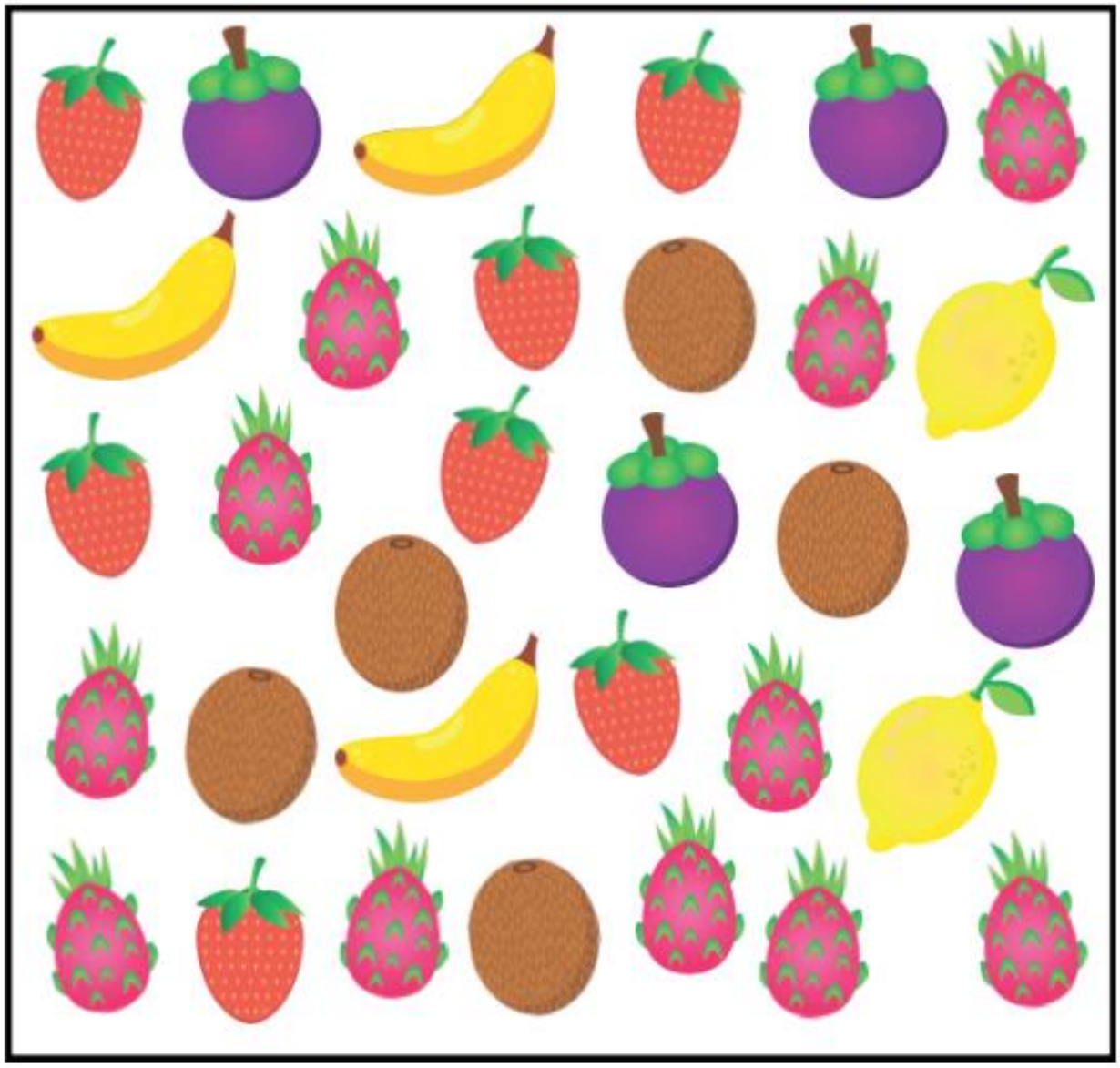

Find and count the following items.

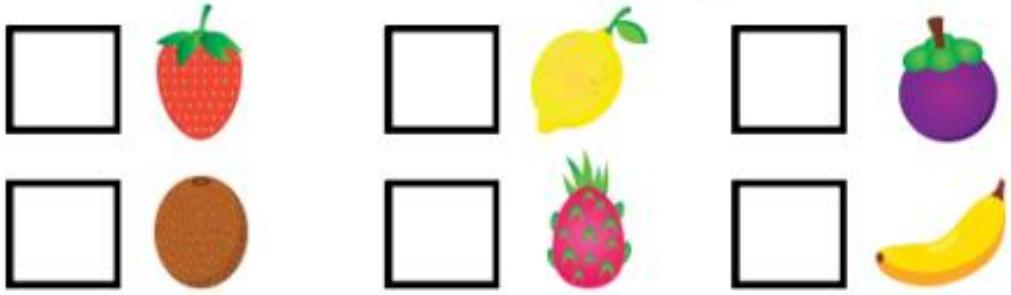

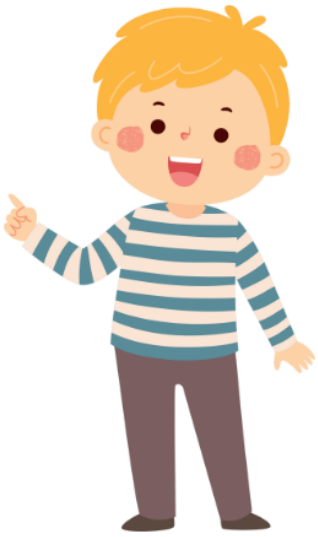

Match the words to the correct part of the body.

neck

chest

nose

foot

hand

ear

nose

eye

hair

leg

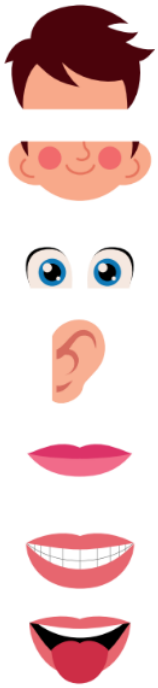

Match the body parts to their names.

- Eyes
- Cheek
- Forehead
- Lips
- Teeth
- Tongue
- Ear

Unscramble the letters and write the name of the body part on the line provided.

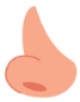

soen

_____

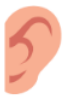

are

_____

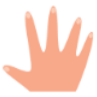

nahn

_____

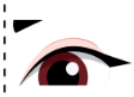

yee

_____

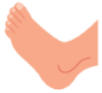

otof

_____

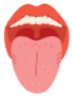

uthom

_____

Fill the Missing Letter to Complete the body parts name

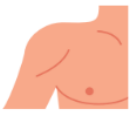

SHOUL_ER

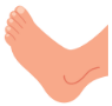

F_OT

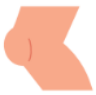

KN_E

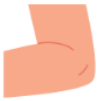

E_BOW

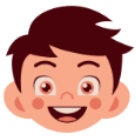

HE_D

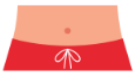

_IPS

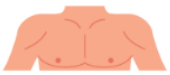

_HEST

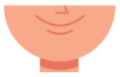

C_IN

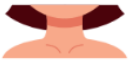

NE_K

Match the Shapes

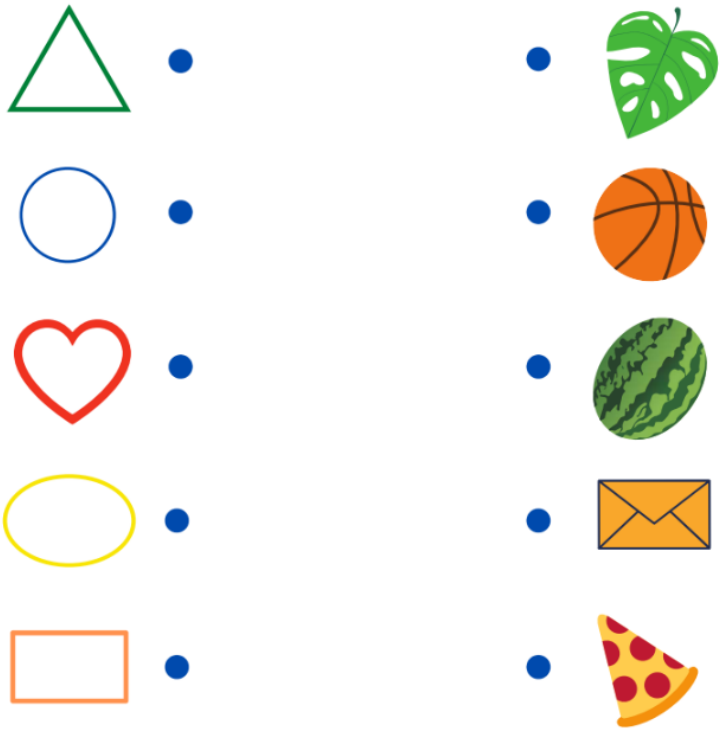

Draw a line to match the shapes

OCCUPATIONS

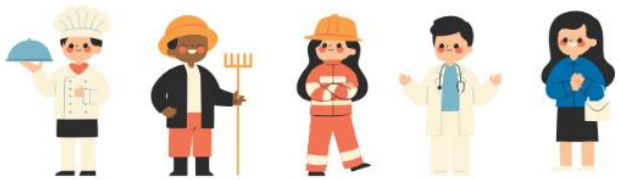

Doctor Farmer Chef

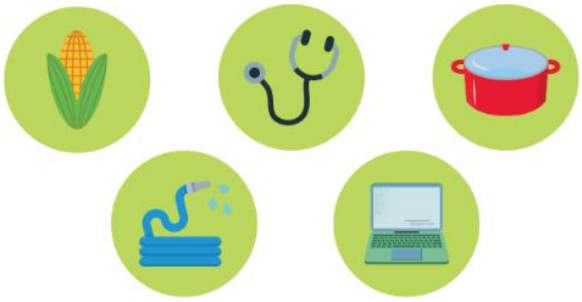

Draw lines to match.

Firefighter Secretary

Look at the pictures and circle the correct words

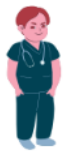 Teacher / Doctor	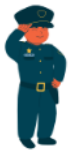 Mail carrier / Police officer
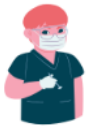 Dentist / Teacher	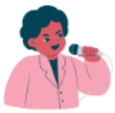 Dancer / Singer
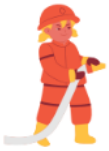 Police officer / Firefighter	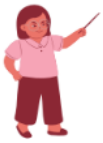 Teacher / Secretary
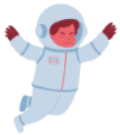 Scientist / Astronaut	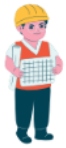 Architect / Mail carrier
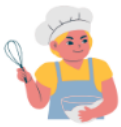 Chef / Waitress	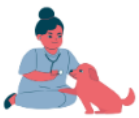 Nurse / Vet

Look at the pictures and circle the correct words

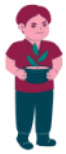 Gardener / Secretary	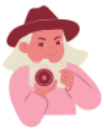 Painter / Photographer
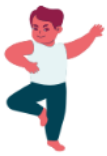 Teacher / Dancer	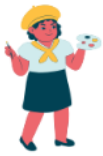 Painter / Writer
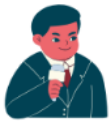 TV Reporter / Singer	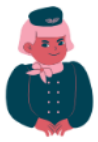 Secretary / Flight Attendant
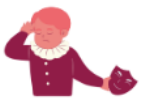 Singer / Actor	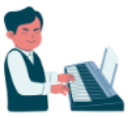 Musician / Writer
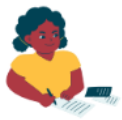 Waitress / Writer	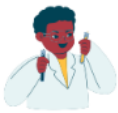 Dentist / Scientist

Name: _____

Fill in the blanks

8 + ☐ = 9	1 + ☐ = 6
2 + ☐ = 4	☐ + 1 = 10
☐ + 3 = 8	4 + ☐ = 9
6 + ☐ = 7	☐ + 2 = 3
☐ + 4 = 6	☐ + 6 = 10
3 + ☐ = 5	8 + ☐ = 9
☐ + 9 = 9	☐ + 6 = 9
1 + ☐ = 3	2 + ☐ = 8

Name Date

FUN ADDITION & SUBTRACTION TO 12 SHEET 2

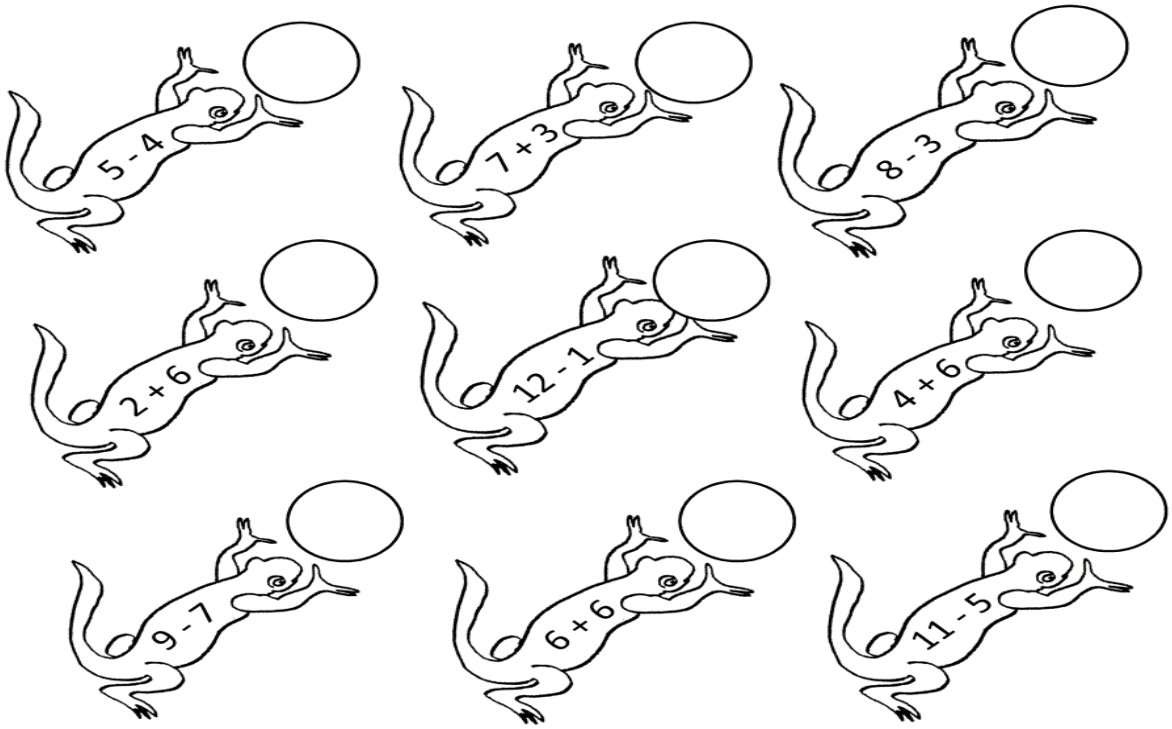

Write in the answers to each fact in Sally's ball.

Shade the balls as follows:
Answers from 0 to 4: red, 5 to 8: green, 9 to 12: blue.

Count to One Hundred (100)

Practice counting to one hundred (100) by filling in the missing numbers below.

1	2						8		
11					16				
		23						29	
						37			
				45					
	52								60
			64						
71							78		
	82				86				
		93						99	

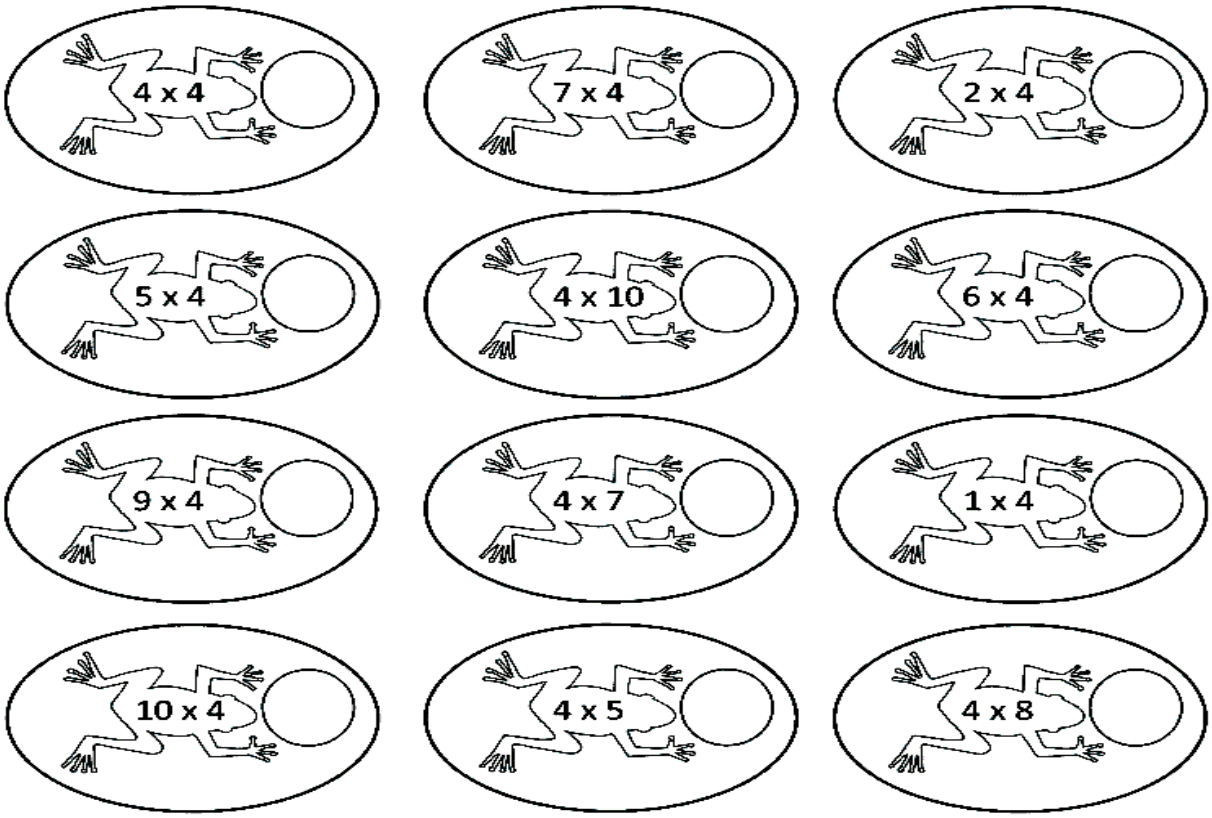

Fill in the Missing Numbers

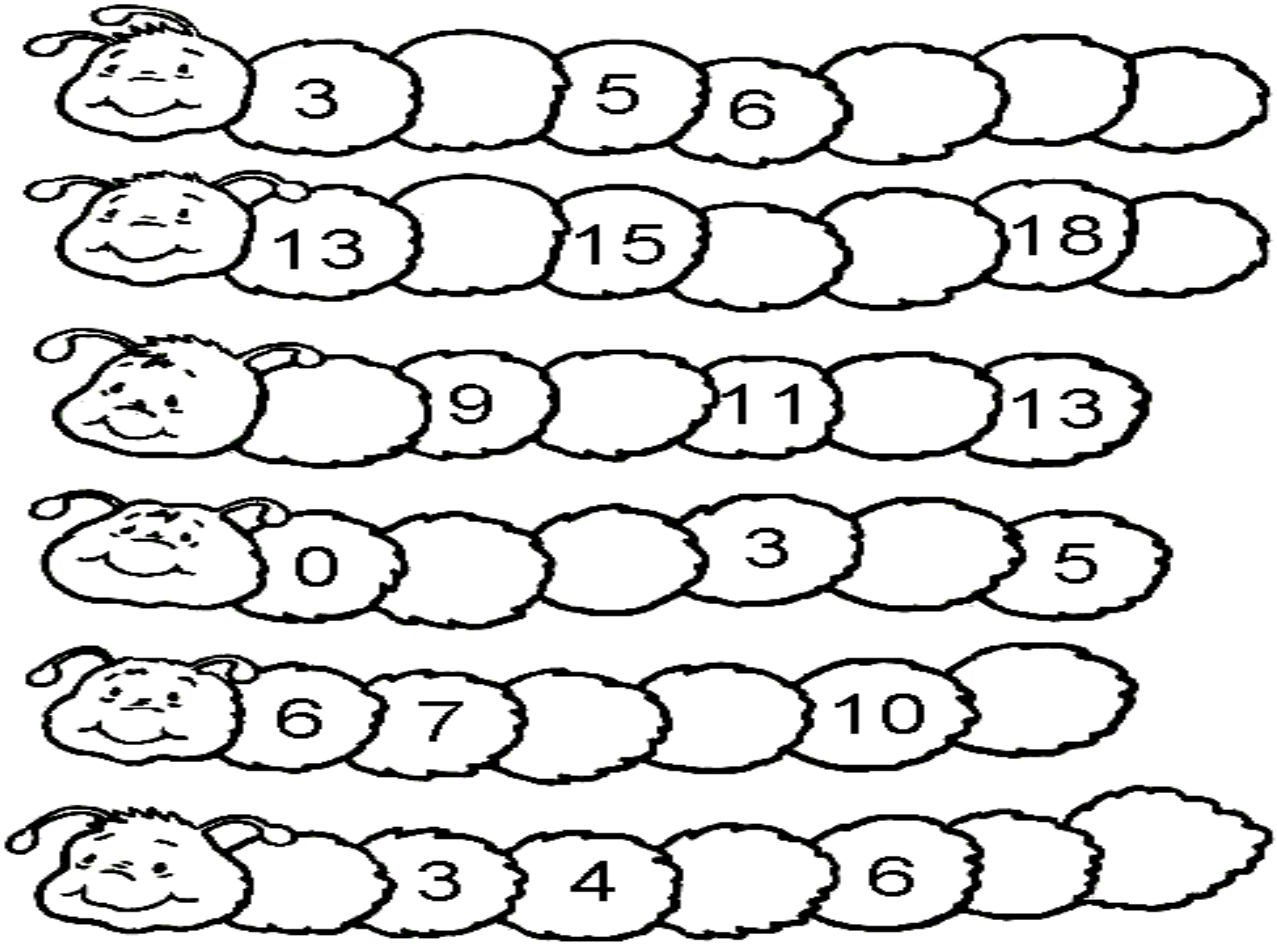

Note: School will re-open on 23/06/2025 (Monday) at school time