Practical 6

a)

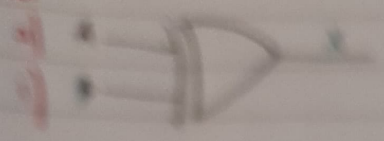

A	B	X
0	0	0
0	1	0
1	0	1
0	1	1
1	1	0

b)

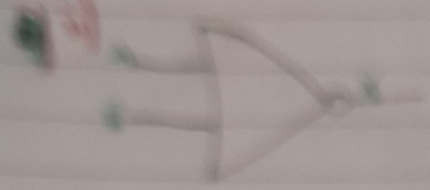

A	B	X
0	0	1
1	0	0
0	1	0
1	1	0

c)

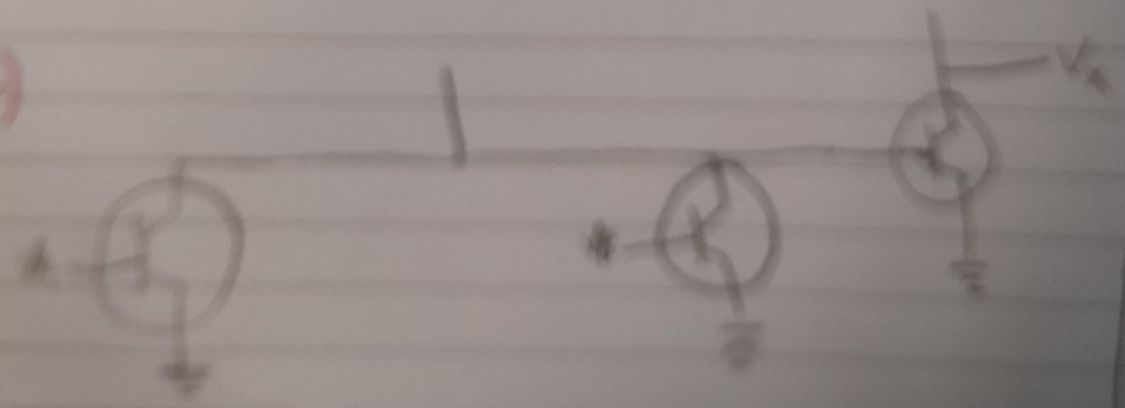

A	B	X
0	0	0
1	0	1
0	1	1
1	1	1

Q2)

c)

d)

Q3)

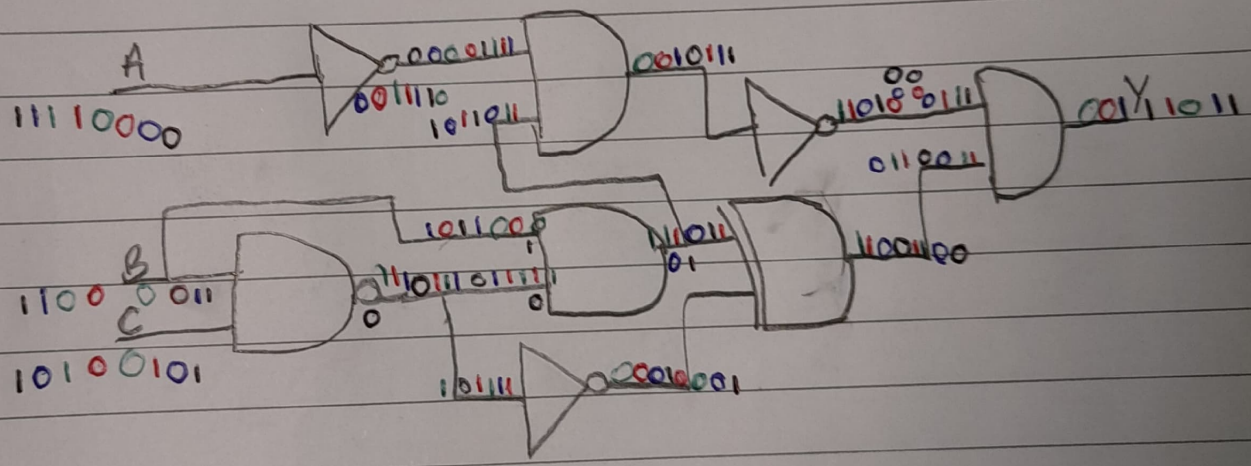

A	B	C	Y
0	0	0	0
0	0	1	0
0	1	0	1
0	1	1	1
1	0	0	1
1	0	1	0
1	1	0	1
1	1	1	1