Skill: Visual ::Worksheet Number :34

1 -

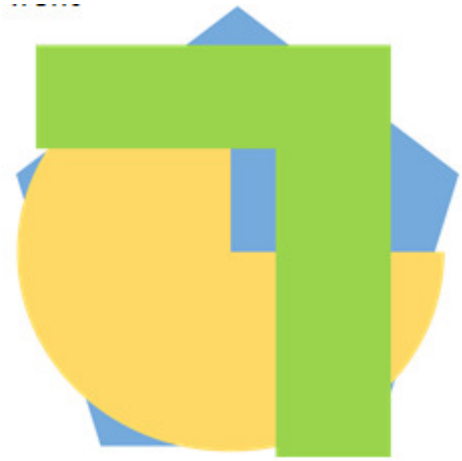

The shapes are put one behind the other. Identify the shape in the SECOND position from the front

a) 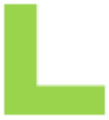

b) 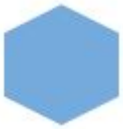

c)

d) 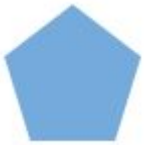

2 -

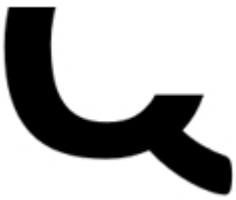

The image given below is part of which English letter?

a) C
b) O
c) D
d) Q

3 -

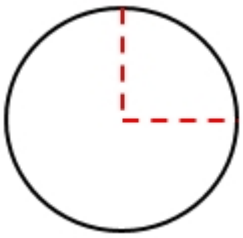

Which image will you get when the piece of paper shown is cut along the red dotted line?

a) 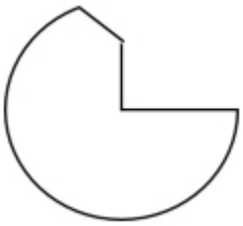

b) 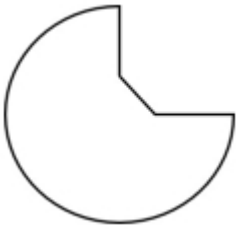

c) 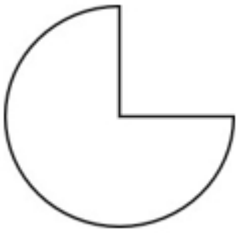

d) 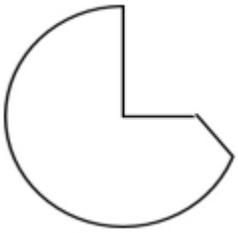

4 -

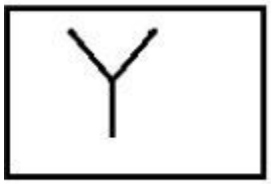

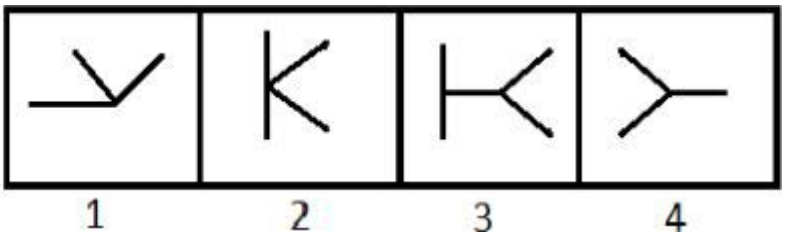

Given below is a figure on the left with a pattern. Which of the four images on the right can be formed by rotating the pattern image given on the left?

a)
1

b)
2

c)
3

d)
4

5 -

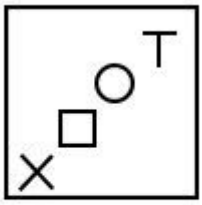

Find the image which is similar to given image X

X.

a) 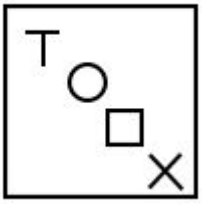

b) 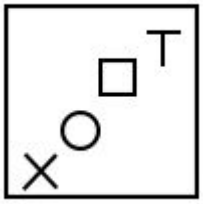

c) 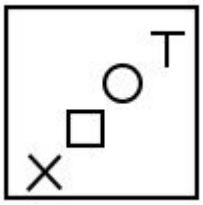

d) 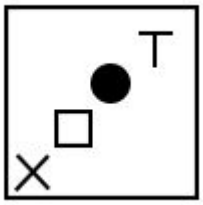

6 -

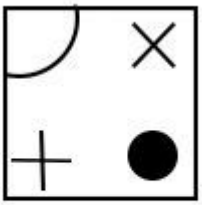

Find the image which is similar to given image X

X.

a) 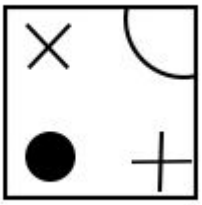

b) 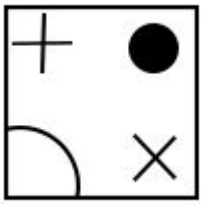

c) 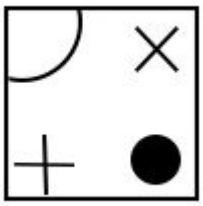

d) 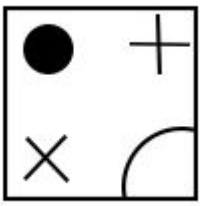

7 -

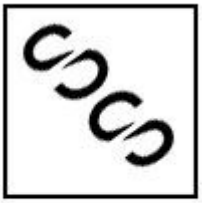

Find the image which is similar to given image X

X.

a) 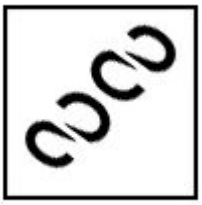

b) 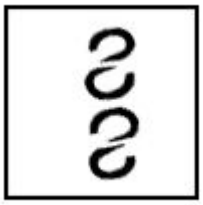

c) 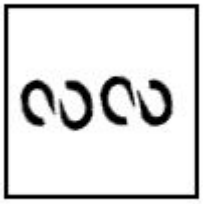

d) 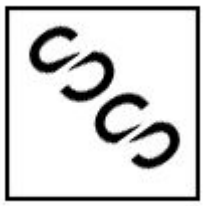

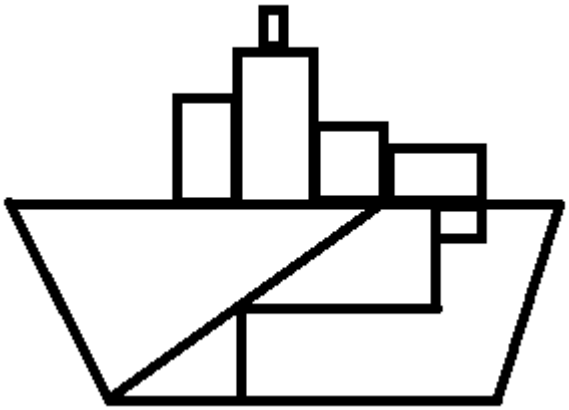

Directions for Questions from 8 to 8: Based on the figure given below, answer the questions that follow.

8 - How many rectangles are there in the given figure?
For the purpose of this question please consider all squares also as rectangles

a) 4
b) 5
c) 6
d) 7

9 -

Which set of shapes should be used to make the IMAGE BELOW?

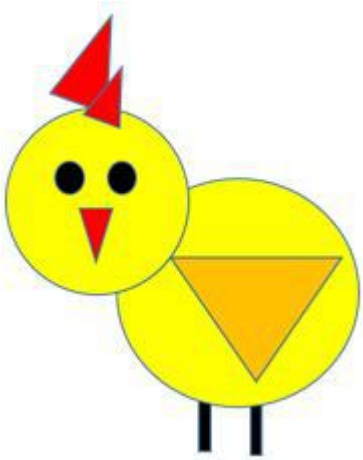

a)

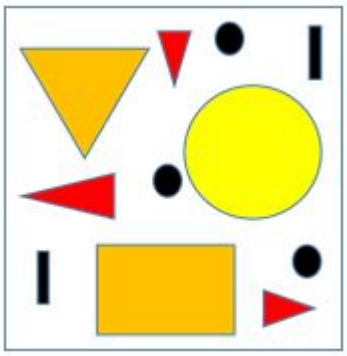

b)

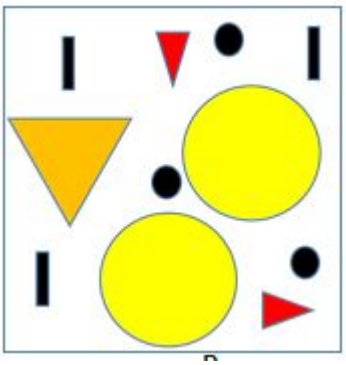

c)

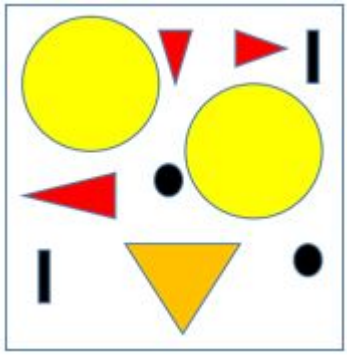

d)

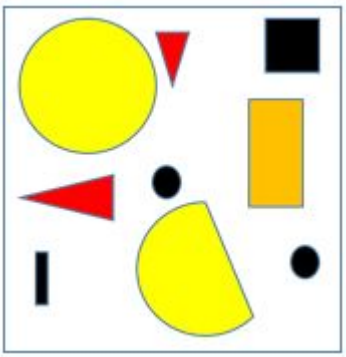

10 -

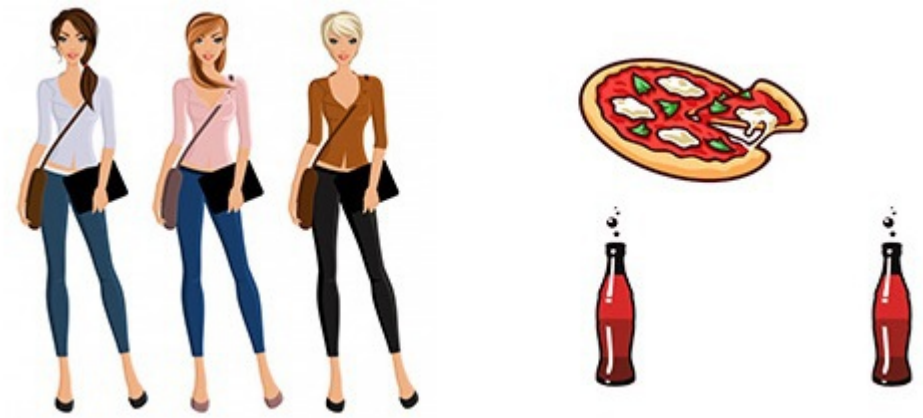

Each girl has one pizza along with one coke for lunch. How many more pizzas and cokes must they order for lunch?

a) 2 pizzas, 1 coke
b) 2 pizza only
c) 3 pizza and 1 coke
d) 1 coke