This file contains the exercises, hints, and solutions for Chapter 1 of the book "Introduction to the Design and Analysis of Algorithms," 3rd edition, by A. Levitin. The problems that might be challenging for at least some students are marked by $\triangleright$; those that might be difficult for a majority of students are marked by $\blacktriangleright$.

Exercises 1.1

1. Do some research on al-Khorezmi (also al-Khwarizmi), the man from whose name the word "algorithm" is derived. In particular, you should learn what the origins of the words "algorithm" and "algebra" have in common.

2. Given that the official purpose of the U.S. patent system is the promotion of the "useful arts," do you think algorithms are patentable in this country? Should they be?

3. a. Write down driving directions for going from your school to your home with the precision required from an algorithm's description.

   b. Write down a recipe for cooking your favorite dish with the precision required by an algorithm.

4. Design an algorithm for computing $\lfloor \sqrt{n} \rfloor$ for any positive integer n. Besides assignment and comparison, your algorithm may only use the four basic arithmetical operations.

5. Design an algorithm to find all the common elements in two sorted lists of numbers. For example, for the lists 2, 5, 5, 5 and 2, 2, 3, 5, 5, 7, the output should be 2, 5, 5. What is the maximum number of comparisons your algorithm makes if the lengths of the two given lists are m and n, respectively?

6. a. Find gcd(31415, 14142) by applying Euclid's algorithm.

   b. Estimate how many times faster it will be to find gcd(31415, 14142) by Euclid's algorithm compared with the algorithm based on checking consecutive integers from $\min\{m, n\}$ down to $\gcd(m, n)$.

7. $\triangleright$ Prove the equality $\gcd(m, n) = \gcd(n, m \bmod n)$ for every pair of positive integers m and n.

8. What does Euclid's algorithm do for a pair of integers in which the first is smaller than the second? What is the maximum number of times this can happen during the algorithm's execution on such an input?

9. a. What is the minimum number of divisions made by Euclid's algorithm among all inputs $1 \leq m, n \leq 10$?

b. What is the maximum number of divisions made by Euclid's algorithm among all inputs $1 \leq m, n \leq 10$?

10. a. Euclid's algorithm, as presented in Euclid's treatise, uses subtractions rather than integer divisions. Write pseudocode for this version of Euclid's algorithm.

    b. ▶ ***Euclid's game*** (see [Bog]) starts with two unequal positive integers on the board. Two players move in turn. On each move, a player has to write on the board a positive number equal to the difference of two numbers already on the board; this number must be new, i.e., different from all the numbers already on the board. The player who cannot move loses the game. Should you choose to move first or second in this game?

11. The ***extended Euclid's algorithm*** determines not only the greatest common divisor d of two positive integers m and n but also integers (not necessarily positive) x and y, such that $mx + ny = d$.

    a. Look up a description of the extended Euclid's algorithm (see, e.g., [KnuI, p. 13]) and implement it in the language of your choice.

    b. Modify your program to find integer solutions to the Diophantine equation $ax + by = c$ with any set of integer coefficients a, b, and c.

12. ▷ *Locker doors* There are n lockers in a hallway, numbered sequentially from 1 to n. Initially, all the locker doors are closed. You make n passes by the lockers, each time starting with locker #1. On the ith pass, $i = 1, 2, ..., n$, you toggle the door of every ith locker: if the door is closed, you open it; if it is open, you close it. After the last pass, which locker doors are open and which are closed? How many of them are open?

Hints to Exercises 1.1

1. It is probably faster to do this by searching the Web, but your library should be able to help, too.

2. One can find arguments supporting either view. There is a well established principle pertinent to the matter, though: scientific facts or mathematical expressions of them are not patentable. (Why do you think it is the case?) But should this preclude granting patents for all algorithms?

3. You may assume that you are writing your algorithms for a human rather than a machine. Still, make sure that your descriptions do not contain obvious ambiguities. Knuth provides an interesting comparison between cooking recipes and algorithms [KnuI, p.6].

4. There is a quite straightforward algorithm for this problem based on the definition of $\lfloor \sqrt{n} \rfloor$.

5. Try to design an algorithm that always makes less than mn comparisons.

6. a. Just follow Euclid's algorithm as described in the text.

   b. Compare the number of divisions made by the two algorithms.

7. Prove that if d divides both m and n (i.e., $m = sd$ and $n = td$ for some positive integers s and t), then it also divides both n and $r = m \bmod n$ and vice versa. Use the formula $m = qn + r$ $(0 \le r < n)$ and the fact that if d divides two integers u and v, it also divides $u + v$ and $u - v$. (Why?)

8. Perform one iteration of the algorithm for two arbitrarily chosen integers $m < n$.

9. The answer to part (a) can be given immediately; the answer to part (b) can be given by checking the algorithm's performance on all pairs $1 < m < n \le 10$.

10. a. Use the equality

$$\gcd(m, n) = \gcd(m - n, n) \text{ for } m \ge n > 0.$$

    b. The key is to figure out the total number of distinct integers that can be written on the board, starting with an initial pair m, n where $m > n \ge 1$. You should exploit a connection of this question to the question of part (a). Considering small examples, especially those with $n = 1$ and $n = 2$, should help, too.

11. Of course, for some coefficients, the equation will have no solutions.

12. Tracing the algorithm by hand for, say, $n = 10$ and studying its outcome should help answering both questions.

Solutions to Exercises 1.1

1. Al-Khwarizmi (9th century C.E.) was a great Arabic scholar, most famous for his algebra textbook. In fact, the word "algebra" is derived from the Arabic title of this book while the word "algorithm" is derived from a translation of Al-Khwarizmi's last name (see, e.g., [KnuI, pp. 1-2], [Knu96, pp. 88-92, 114]).

2. This legal issue has yet to be settled. The current legal state of affairs distinguishes mathematical algorithms, which are not patentable, from other algorithms, which may be patentable if implemented as computer programs (e.g., [Cha00]).

3. n/a

4. A straightforward algorithm that does not rely on the availability of an approximate value of $\sqrt{n}$ can check the squares of consecutive positive integers until the first square exceeding n is encountered. The answer will be the number's immediate predecessor. Note: A much faster algorithm for solving this problem can be obtained by using Newton's method (see Sections 11.4 and 12.4).

5. Initialize the list of common elements to empty. Starting with the first elements of the lists given, repeat the following until one of the lists becomes empty. Compare the current elements of the two lists: if they are equal, add this element to the list of common elements and move to the next elements of both lists (if any); otherwise, move to the element following the smaller of the two involved in the comparison.
   The maximum number of comparisons, which is made by this algorithm on some lists with no common elements such as the first m positive odd numbers and the first n positive even numbers, is equal to $m + n - 1$.

6. a. $\gcd(31415, 14142) = \gcd(14142, 3131) = \gcd(3131, 1618) = \gcd(1618, 1513) = \gcd(1513, 105) = \gcd(1513, 105) = \gcd(105, 43) = \gcd(43, 19) = \gcd(19, 5) = \gcd(5, 4) = \gcd(4, 1) = \gcd(1, 0) = 1$.

   b. To answer the question, we need to compare the number of divisions the algorithms make on the input given. The number of divisions made by Euclid's algorithm is 11 (see part a). The number of divisions made by the consecutive integer checking algorithm on each of its 14142 iterations is either 1 and 2; hence the total number of multiplications is between $1{\cdot}14142$ and $2{\cdot}14142$. Therefore, Euclid's algorithm will be between $1{\cdot}14142/11 \approx 1300$ and $2{\cdot}14142/11 \approx 2600$ times faster.

7. Let us first prove that if d divides two integers u and v, it also divides both $u+v$ and $u-v$. By definition of division, there exist integers s and t such that $u = sd$ and $v = td$. Therefore

$$u \pm v = sd \pm td = (s \pm t)d,$$

i.e., d divides both $u+v$ and $u-v$.

Also note that if d divides u, it also divides any integer multiple ku of u. Indeed, since d divides u, $u = sd$. Hence

$$ku = k(sd) = (ks)d,$$

i.e., d divides ku.

Now we can prove the assertion in question. For any pair of positive integers m and n, if d divides both m and n, it also divides both n and $r = m \bmod n = m - qn$. Similarly, if d divides both n and $r = m \bmod n = m - qn$, it also divides both $m = r + qn$ and n. Thus, the two pairs (m, n) and (n, r) have the same finite nonempty set of common divisors, including the largest element in the set, i.e., $\gcd(m, n) = \gcd(n, r)$.

8. For any input pair m, n such that $0 \le m < n$, Euclid's algorithm simply swaps the numbers on the first iteration:

$$\gcd(m, n) = \gcd(n, m)$$

because $m \bmod n = m$ if $m < n$. Such a swap can happen only once since $\gcd(m, n) = \gcd(n, m \bmod n)$ implies that the first number of the new pair (n) will be greater than its second number $(m \bmod n)$ after every iteration of the algorithm.

9. a. For any input pair $m \ge n \ge 1$, in which m is a multiple of n, Euclid's algorithm makes exactly one division; it is the smallest number possible for two positive numbers.

   b. The answer is 5 divisions, which is made by Euclid's algorithm in computing $\gcd(5, 8)$. It is not too time consuming to get this answer by examining the number of divisions made by the algorithm on all input pairs $1 < m < n \le 10$.
   Note: A pertinent general result (see [KnuII, p. 360]) is that for any input pair m, n where $0 \le n < N$, the number of divisions required by Euclid's algorithm to compute $\gcd(m, n)$ is at most $\lfloor \log_\phi (3-\phi)N) \rfloor$ where $\phi = (1 + \sqrt{5})/2$.

10. a. Here is a nonrecursive version:

Algorithm *Euclid2*(m, n)
//Computes $\gcd(m, n)$ by Euclid's algorithm based on subtractions
//Input: Two nonnegative integers m and n not both equal to 0
//Output: The greatest common divisor of m and n
while $n \neq 0$ **do**
  if $m < n$ $swap(m, n)$
    $m \leftarrow m - n$
return m

b. It is not too difficult to prove that the integers that can be written on the board are the integers generated by the subtraction version of Euclid's algorithm and only them. Although the order in which they appear on the board may vary, their total number always stays the same: It is equal to $m/\gcd(m, n)$, where m is the maximum of the initial numbers, which includes two integers of the initial pair. Hence, the total number of possible moves is $m/\gcd(m, n) - 2$. Consequently, if $m/\gcd(m, n)$ is odd, one should choose to go first; if it is even, one should choose to go second.

11. n/a

12. Since all the doors are initially closed, a door will be open after the last pass if and only if it is toggled an odd number of times. Door i $(1 \leq i \leq n)$ is toggled on pass j $(1 \leq j \leq n)$ if and only if j divides i. Hence, the total number of times door i is toggled is equal to the number of its divisors. Note that if j divides i, i.e. $i = jk$, then k divides i too. Hence all the divisors of i can be paired (e.g., for $i = 12$, such pairs are 1 and 12, 2 and 6, 3 and 4) unless i is a perfect square (e.g., for $i = 16$, 4 does not have another divisor to be matched with). This implies that i has an odd number of divisors if and only if it is a perfect square, i.e., $i = j^2$. Hence doors that are in the positions that are perfect squares and only such doors will be open after the last pass. The total number of such positions not exceeding n is equal to $\lfloor\sqrt{n}\rfloor$: these numbers are the squares of the positive integers between 1 and $\lfloor\sqrt{n}\rfloor$ inclusively.

Exercises 1.2

1. *Old World puzzle* A peasant finds himself on a riverbank with a wolf, a goat, and a head of cabbage. He needs to transport all three to the other side of the river in his boat. However, the boat has room for only the peasant himself and one other item (either the wolf, the goat, or the cabbage). In his absence, the wolf would eat the goat, and the goat would eat the cabbage. Solve this problem for the peasant or prove it has no solution. (Note: The peasant is a vegetarian but does not like cabbage and hence can eat neither the goat nor the cabbage to help him solve the problem. And it goes without saying that the wolf is a protected species.)

2. *New World puzzle* There are four people who want to cross a rickety bridge; they all begin on the same side. You have 17 minutes to get them all across to the other side. It is night, and they have one flashlight. A maximum of two people can cross the bridge at one time. Any party that crosses, either one or two people, must have the flashlight with them. The flashlight must be walked back and forth; it cannot be thrown, for example. Person 1 takes 1 minute to cross the bridge, person 2 takes 2 minutes, person 3 takes 5 minutes, and person 4 takes 10 minutes. A pair must walk together at the rate of the slower person's pace. (Note: According to a rumor on the Internet, interviewers at a well-known software company located near Seattle have given this problem to interviewees.)

3. Which of the following formulas can be considered an algorithm for computing the area of a triangle whose side lengths are given positive numbers a, b, and c?

   a. $S = \sqrt{p(p-a)(p-b)(p-c)}$, where $p = (a+b+c)/2$

   b. $S = \frac{1}{2}bc \sin A$, where A is the angle between sides b and c

   c. $S = \frac{1}{2}ah_a$, where h_a is the height to base a

4. Write pseudocode for an algorithm for finding real roots of equation $ax^2 + bx + c = 0$ for arbitrary real coefficients a, b, and c. (You may assume the availability of the square root function $sqrt(x)$.)

5. Describe the standard algorithm for finding the binary representation of a positive decimal integer

   a. in English.

   b. in pseudocode.

6. Describe the algorithm used by your favorite ATM machine in dispensing cash. (You may give your description in either English or pseudocode, whichever you find more convenient.)

7. a. Can the problem of computing the number π be solved exactly?

   b. How many instances does this problem have?

   c. Look up an algorithm for this problem on the Internet.

8. Give an example of a problem other than computing the greatest common divisor for which you know more than one algorithm. Which of them is simpler? Which is more efficient?

9. Consider the following algorithm for finding the distance between the two closest elements in an array of numbers.

```
Algorithm MinDistance(A[0..n − 1])
//Input: Array A[0..n − 1] of numbers
//Output: Minimum distance between two of its elements
dmin ← ∞
for i ← 0 to n − 1 do
    for j ← 0 to n − 1 do
        if i ≠ j and |A[i] − A[j]| < dmin
          dmin ← |A[i] − A[j]|
return dmin
```

Make as many improvements as you can in this algorithmic solution to the problem. If you need to, you may change the algorithm altogether; if not, improve the implementation given.

10. One of the most influential books on problem solving, titled *How To Solve It* [Pol57], was written by the Hungarian-American mathematician George Pólya (1887–1985). Pólya summarized his ideas in a four-point summary. Find this summary on the Internet or, better yet, in his book, and compare it with the plan outlined in Section 1.2. What do they have in common? How are they different?

Hints to Exercises 1.2

1. The peasant would have to make several trips across the river, starting with the only one possible.

2. Unlike the Old World puzzle of Problem 1, the first move solving this puzzle is not obvious.

3. The principal issue here is a possible ambiguity.

4. Your algorithm should work correctly for all possible values of the coefficients, including zeros.

5. You almost certainly learned this algorithm in one of your introductory programming courses. If this assumption is not true, you have a choice between designing such an algorithm on your own or looking it up.

6. You may need to make a field trip to refresh your memory.

7. Question (a) is difficult, though the answer to it—discovered in 1760s by the German mathematician Johann Lambert —is well-known. By comparison, question (b) is incomparably simpler.

8. You probably know two or more different algorithms for sorting an array of numbers.

9. You can: decrease the number of times the inner loop is executed, make that loop run faster (at least for some inputs), or, more significantly, design a faster algorithm from scratch.

10. n/a

Solutions to Exercises 1.2

1. Let `P`, `w`, `g`, and `c` stand for the peasant, wolf, goat, and cabbage head, respectively. The following is one of the two principal sequences that solve the problem:

	`P g`	`g`	`Pwg`	`w`	`Pw c`	`w c`	`Pwgc`
`Pwgc`	`w c`	`Pw c`	`c`	`P gc`	`g`	`P g`	

   Note: This problem is revisited later in the book (see Section 6.6).

2. Let 1, 2, 5, 10 be labels representing the men of the problem, f represent the flashlight's location, and the number in the parenthesis be the total amount of time elapsed. The following sequence of moves solves the problem:

	f,1,2	2	f,2,5,10	5,10	f,1,2,5,10
(0)	(2)	(3)	(13)	(15)	(17)
f,1,2,5,10	5,10	f,1,5,10	1	f,1,2	

3. a. The formula can be considered an algorithm if we assume that we know how to compute the square root of an arbitrary positive number.

   b. The difficulty here lies in computing $\sin A$. Since the formula says nothing about how it has to be computed, it should not be considered an algorithm. This is true even if we assume, as we did for the square root function, that we know how to compute the sine of a given angle. (There are several algorithms for doing this but only approximately, of course.) The problem is that the formula says nothing about how to compute angle A either.

   c. The formula says nothing about how to compute h_a.

4. **Algorithm** *Quadratic*(a, b, c)
   //The algorithm finds real roots of equation $ax^2 + bx + c = 0$
   //Input: Real coefficients a, b, c
   //Output: The real roots of the equation or a message about their absence
   if $a \neq 0$
   $D \leftarrow b * b - 4 * a * c$
   if $D > 0$
   $temp \leftarrow 2 * a$
   $x1 \leftarrow (-b + sqrt(D))/temp$
   $x2 \leftarrow (-b - sqrt(D))/temp$

```
        return x1, x2
    else if D = 0 return −b/(2 ∗ a)
    else return 'no real roots'
else //a = 0
    if b ≠ 0 return −c/b
    else //a = b = 0
        if c = 0 return 'all real numbers'
        else return 'no real roots'
```

Note: See a more realistic algorithm for this problem in Section 11.4.

5. a. Divide the given number n by 2: the remainder r_n (0 or 1) will be the next (from right to left) digit of the binary representation in question. Replace n by the quotient of the last division and repeat this operation until n becomes 0.

   b. **Algorithm** *Binary*(n)
   //The algorithm implements the standard method for finding
   //the binary expansion of a positive decimal integer
   //Input: A positive decimal integer n
   //Output: The list $b_k\ b_{k-1}...b_1\ b_0$ of n's binary digits
   $k \leftarrow 0$
   while $n \neq 0$
   $\quad b_k \leftarrow n \bmod 2$
   $\quad n \leftarrow \lfloor n/2 \rfloor$
   $\quad k \leftarrow k + 1$

6. n/a

7. a. π, as an irrational number, can be computed only approximately.

   b. It is natural to consider, as an instance of this problem, computing π's value with a given level of accuracy, say, with n correct decimal digits. With this interpretation, the problem has infinitely many instances.

8. n/a

9. The following improved version considers the same pair of elements only once and avoids recomputing the same expression in the innermost loop:

Algorithm *MinDistance2*($A[0..n-1]$)
//Input: An array $A[0..n-1]$ of numbers
//Output: The minimum distance d between two of its elements

```
dmin ← ∞
for i ← 0 to n − 2 do
    for j ← i + 1 to n − 1 do
        temp ← |A[i] − A[j]|
        if temp < dmin
            dmin ← temp
return dmin
```

A faster algorithm is based on the idea of presorting (see Section 6.1).

10. Pólya's general four-point approach is:
    1. Understand the problem
    2. Devise a plan
    3. Implement the plan
    4. Look back/check

Exercises 1.3

1. Consider the algorithm for the sorting problem that sorts an array by counting, for each of its elements, the number of smaller elements and then uses this information to put the element in its appropriate position in the sorted array:

Algorithm *ComparisonCountingSort*($A[0..n-1]$, $S[0..n-1]$)
//Sorts an array by comparison counting
//Input: Array $A[0..n-1]$ of orderable values
//Output: Array $S[0..n-1]$ of A's elements sorted in nondecreasing order
for $i \leftarrow 0$ **to** $n-1$ **do**
    $Count[i] \leftarrow 0$
for $i \leftarrow 0$ **to** $n-2$ **do**
    for $j \leftarrow i+1$ **to** $n-1$ **do**
        if $A[i] < A[j]$
            $Count[j] \leftarrow Count[j] + 1$
        else $Count[i] \leftarrow Count[i] + 1$
for $i \leftarrow 0$ **to** $n-1$ **do**
    $S[Count[i]] \leftarrow A[i]$

a. Apply this algorithm to sorting the list 60, 35, 81, 98, 14, 47.

b. Is this algorithm stable?

c. Is it in place?

2. Name the algorithms for the searching problem that you already know. Give a good succinct description of each algorithm in English. (If you know no such algorithms, use this opportunity to design one.)

3. Design a simple algorithm for the string-matching problem.

4.

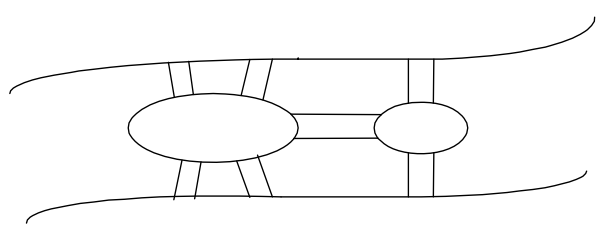

Königsberg bridges The Königsberg bridge puzzle is universally accepted as the problem that gave birth to graph theory. It was solved by the great Swiss-born mathematician Leonhard Euler (1707–1783). The problem asked whether one could, in a single stroll, cross all seven bridges of the city of Königsberg exactly once and return to a starting point. Following is a sketch of the river with its two islands and seven bridges:

a. State the problem as a graph problem.

b. Does this problem have a solution? If you believe it does, draw such a stroll; if you believe it does not, explain why and indicate the smallest number of new bridges that would be required to make such a stroll possible.

5.

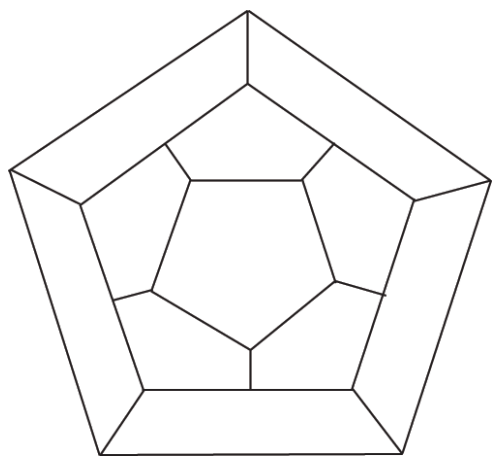

Icosian Game A century after Euler's discovery (see Problem 4), another famous puzzle—this one invented by the renown Irish mathematician Sir William Hamilton (1805-1865)—was presented to the world under the name of the Icosian Game. The game was played on a circular wooden board on which the following graph was carved:

Find a ***Hamiltonian circuit***—a path that visits all the graph's vertices exactly once before returning to the starting vertex—for this graph.

6. Consider the following problem: Design an algorithm to determine the best route for a subway passenger to take from one designated station to another in a well-developed subway system similar to those in such cities as Washington, D.C., and London, UK.

   a. The problem's statement is somewhat vague, which is typical of real-life problems. In particular, what reasonable criterion can be used for defining the "best" route?

   b. How would you model this problem by a graph?

7. a. Rephrase the traveling salesman problem in combinatorial object terms.

   b. Rephrase the graph-coloring problem in combinatorial object terms.

8.

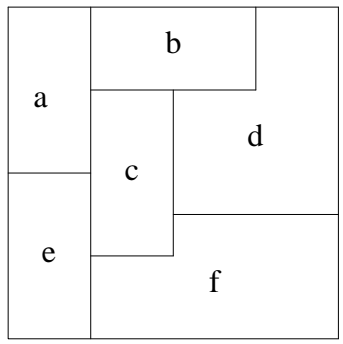

Consider the following map:

a. Explain how we can use the graph-coloring problem to color the map so that no two neighboring regions are colored the same.

b. Use your answer to part (a) to color the map with the smallest number of colors.

9. Design an algorithm for the following problem: Given a set of n points in the Cartesian plane, determine whether all of them lie on the same circumference.

10. Write a program that reads as its inputs the (x, y) coordinates of the endpoints of two line segments P_1Q_1 and P_2Q_2 and determines whether the segments have a common point.

Hints to Exercises 1.3

1. Trace the algorithm on the input given. Use the definitions of stability and being in-place that were introduced in the section.

2. If you do not recall any searching algorithms, you should design a simple searching algorithm (without succumbing to the temptation to find one in the latter chapters of the book).

3. This algorithm is introduced later in the book, but you should have no trouble to design it on your own.

4. If you have not encountered this problem in your previous courses, you may look up the answers on the Web or in a discrete structures textbook. The answers are, in fact, surprisingly simple.

5. No efficient algorithm for solving this problem for an arbitrary graph is known. This particular graph does have Hamiltonian circuits that are not difficult to find. (You need to find just one of them.)

6. a. Put yourself (mentally) in a passenger's place and ask yourself what criterion for the "best" route you would use. Then think of people that may have different needs.

   b. The representation of the problem by a graph is straightforward. Give some thoughts, though, to stations where trains can be changed.

7. a. What are tours in the traveling salesman problem?

   b. It would be natural to consider vertices colored the same color as elements of the same subset.

8. Create a graph whose vertices represent the map's regions. You will have to decide on the edges on your own.

9. Assume that the circumference in question exists and find its center first. Also, do not forget to give a special answer for $n \leq 2$.

10. Be careful not to miss some special cases of the problem.

Solutions to Exercises 1.3

1. a. Sorting 60, 35, 81, 98, 14, 47 by comparison counting will work as follows:

Array $A[0..5]$		60	35	81	98	14	47
Initially	$Count[]$	0	0	0	0	0	0
After pass $i = 0$	$Count[]$	3	0	1	1	0	0
After pass $i = 1$	$Count[]$		1	2	2	0	1
After pass $i = 2$	$Count[]$			4	3	0	1
After pass $i = 3$	$Count[]$				5	0	1
After pass $i = 4$	$Count[]$					0	2
Final state	$Count[]$	3	1	4	5	0	2
Array $S[0..5]$		14	35	47	60	81	98

b. The algorithm is not stable. Consider, as a counterexample, the result of its application to $1'$, $1''$.

c. The algorithm is not in place because it uses two extra arrays of size n: *Count* and S.

2. Answers may vary but most students should be familiar with sequential search, binary search, binary tree search and, possibly, hashing from their introductory programming courses.

3. Align the pattern with the beginning of the text. Compare the corresponding characters of the pattern and the text left-to right until either all the pattern characters are matched (then stop—the search is successful) or the algorithm runs out of the text's characters (then stop—the search is unsuccessful) or a mismatching pair of characters is encountered. In the latter case, shift the pattern one position to the right and resume the comparisons.

4. a.

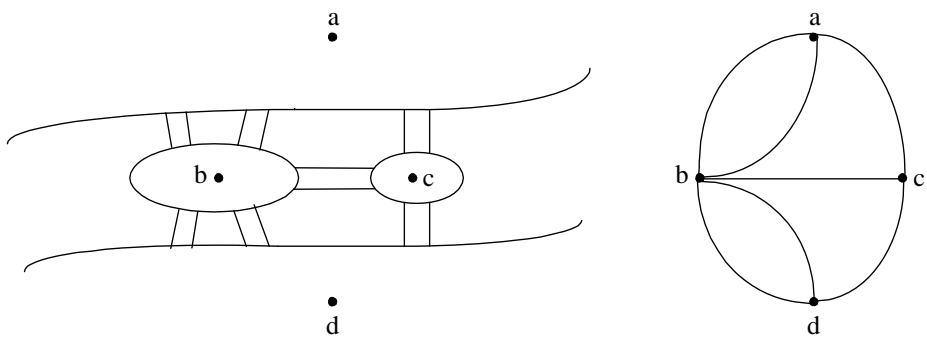

If we represent each of the river's banks and each of the two islands by

vertices and the bridges by edges, we will get the following graph:

(This is, in fact, a multigraph, not a graph, because it has more than one edge between the same pair of vertices. But this doesn't matter for the issue at hand.) The question is whether there exists a path (i.e., a sequence of adjacent vertices) in this multigraph that traverses all the edges exactly once and returns to a starting vertex. Such paths are called *Eulerian circuits*; if a path traverses all the edges exactly once but does not return to its starting vertex, it is called an *Eulerian path*.

b. Euler proved that an Eulerian circuit exists in a connected (multi)graph if and only if all its vertices have even degrees, where the degree of a vertex is defined as the number of edges for which it is an endpoint. Also, an Eulerian path exists in a connected (multi)graph if and only if it has exactly two vertices of odd degrees; such a path must start at one of those two vertices and end at the other. Hence, for the multigraph of the puzzle, there exists neither an Eulerian circuit nor an Eulerian path because all its four vertices have odd degrees.

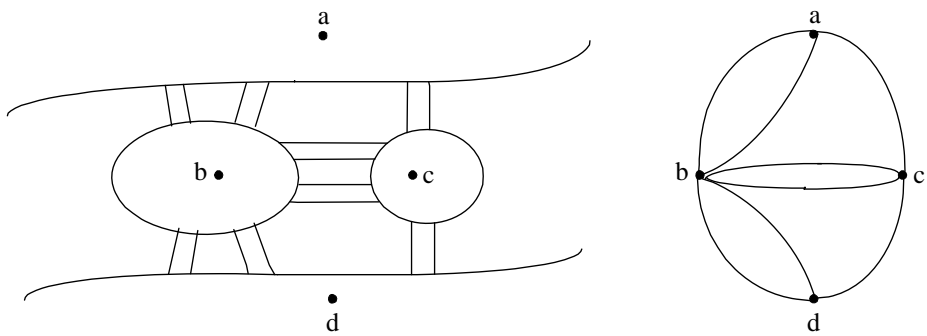

If we are to be satisfied with an Eulerian path, two of the multigraph's vertices must be made even. This can be accomplished by adding one new bridge connecting the same places as the existing bridges. For example, a new bridge between the two islands would make possible, among others,

the walk $a - b - c - a - b - d - c - b - d$.

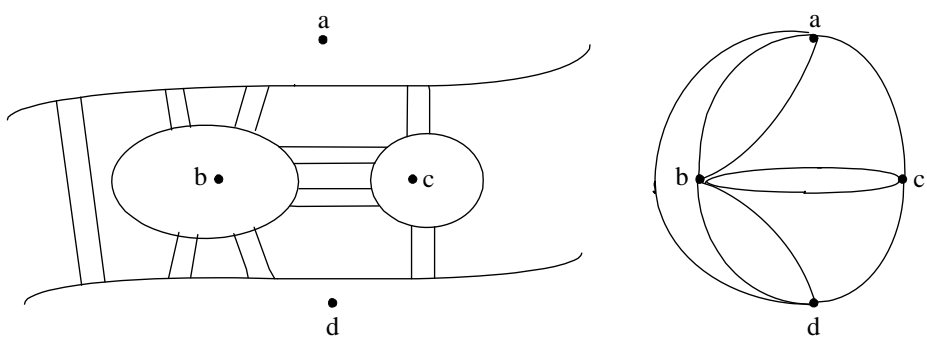

If we want a walk that returns to its starting point, all the vertices in the corresponding multigraph must be even. Since a new bridge/edge changes the parity of two vertices, at least two new bridges/edges will be needed. For example, here is one such "enhancement":

This would make possible $a - b - c - a - b - d - c - b - d - a$, among several other such walks.

5.

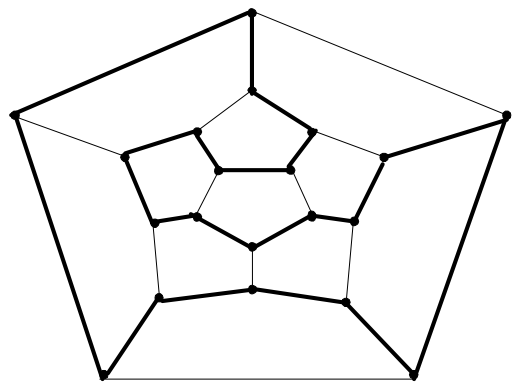

A Hamiltonian circuit is marked on the graph below:

6. a. At least three "reasonable" criteria come to mind: the fastest trip, a trip with the smallest number of train stops, and a trip that requires the smallest number of train changes. Note that the first criterion requires the information about the expected traveling time between stations and the time needed for train changes whereas the other two criteria do not require such information.

   b. A natural approach is to mimic subway plans by representing stations by vertices of a graph, with two vertices connected by an edge if there is a train line between the corresponding stations. If the time spent on changing a train is to be taken into account (e.g., because the station in question is on more than one line), the station should be represented by more then one vertex.

7. a. Find a permutation of n given cities for which the sum of the distances between consecutive cities in the permutation plus the distance between its last and first city is as small as possible.

   b. Partition all the graph's vertices into the smallest number of disjoint subsets so that there is no edge connecting vertices from the same subset.

8. a.

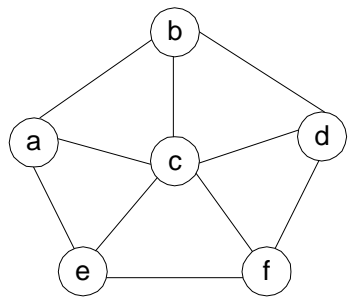

Create a graph whose vertices represent the map's regions and the edges connect two vertices if and only if the corresponding regions have a common border (and therefore cannot be colored the same color). Here

is the graph for the map given:

Solving the graph coloring problem for this graph yields the map's coloring with the smallest number of colors possible.

b. Without loss of generality, we can assign colors 1 and 2 to vertices c and a, respectively. This forces the following color assignment to the remaining vertices: 3 to b, 2 to d, 3 to f, 4 to e. Thus, the smallest number of colors needed for this map is four.

Note: It's a well-known fact that *any* map can be colored in four colors or less. This problem—known as the Four-Color Problem—has remained unresolved for more than a century until 1976 when it was finally solved by the American mathematicians K. Appel and W. Haken by a combination of mathematical arguments and extensive computer use.

9. If $n = 2$, the answer is always "yes"; so, we may assume that $n \geq 3$. Select three points P_1, P_2, and P_3 from the set given. Write an equation of the perpendicular bisector l_1 of the line segment with the endpoints at P_1 and P_2, which is the locus of points equidistant from P_1 and P_2. Write an equation of the perpendicular bisector l_2 of the line segment with the endpoints at P_2 and P_3, which is the locus of points equidistant from P_2 and P_3. Find the coordinates (x, y) of the intersection point P of the lines l_1 and l_2 by solving the system of two equations in two unknowns x and y. (If the system has no solutions, return "no": such a circumference does not exist.) Compute the distances (or much better yet the distance squares!) from P to each of the points P_i, $i = 3, 4, ..., n$ and check whether all of them are the same: if they are, return "yes," otherwise, return "no".

10. n/a

Exercises 1.4

1. Describe how one can implement each of the following operations on an array so that the time it takes does not depend on the array's size n.

   a. Delete the ith element of an array ($1 \leq i \leq n$).

   b. Delete the ith element of a sorted array (the remaining array has to stay sorted, of course).

2. If you have to solve the searching problem for a list of n numbers, how can you take advantage of the fact that the list is known to be sorted? Give separate answers for

   a. lists represented as arrays.

   b. lists represented as linked lists.

3. a. Show the stack after each operation of the following sequence that starts with the empty stack:

   push(a), push(b), pop, push(c), push(d), pop

   b. Show the queue after each operation of the following sequence that starts with the empty queue:

   enqueue(a), enqueue(b), dequeue, enqueue(c), enqueue(d), dequeue

4. a. Let A be the adjacency matrix of an undirected graph. Explain what property of the matrix indicates that
   i. the graph is complete.
   ii. the graph has a loop, i.e., an edge connecting a vertex to itself.
   iii. the graph has an isolated vertex, i.e., a vertex with no edges incident to it.

   b. Answer the same questions for the adjacency list representation.

5. Give a detailed description of an algorithm for transforming a free tree into a tree rooted at a given vertex of the free tree.

6. Prove the inequalities that bracket the height of a binary tree with n vertices:

   $$\lfloor \log_2 n \rfloor \leq h \leq n - 1.$$

7. Indicate how the ADT priority queue can be implemented as

   a. an (unsorted) array.

b. a sorted array.

c. a binary search tree.

8. How would you implement a dictionary of a reasonably small size n if you knew that all its elements are distinct (e.g., names of 50 states of the United States)? Specify an implementation of each dictionary operation.

9. For each of the following applications, indicate the most appropriate data structure:

   a. answering telephone calls in the order of their known priorities.

   b. sending backlog orders to customers in the order they have been received.

   c. implementing a calculator for computing simple arithmetical expressions.

10. *Anagram checking* Design an algorithm for checking whether two given words are anagrams, i.e., whether one word can be obtained by permuting the letters of the other. (For example, the words *tea* and *eat* are anagrams.)

Hints to Exercises 1.4

1. a. Take advantage of the fact that the array is not sorted.

   b. We used this trick in implementing one of the algorithms in Section 1.1.

2. a. For a sorted array, there is a spectacularly efficient algorithm you almost certainly have heard about.

   b. Unsuccessful searches can be made faster.

3. a. *Push(x)* puts x on the top of the stack; *pop* deletes the item from the top of the stack.

   b. *Enqueue(x)* adds x to the rear of the queue; *dequeue* deletes the item from the front of the queue.

4. Just use the definitions of the graph properties in question and data structures involved.

5. There are two well-known algorithms that can solve this problem. The first uses a stack, the second uses a queue. Although these algorithms are discussed later in the book, do not miss this chance to discover them by yourself!

6. The inequality $h \leq n-1$ follows immediately from the height's definition. The lower bound inequality follows from inequality $2^{h+1} - 1 \geq n$, which can be proved by considering the largest number of vertices a binary tree of height h can have.

7. You need to indicate how each of the three operations of the priority queue will be implemented.

8. Because of insertions and deletions, using an array of the dictionary's elements (sorted or unsorted) is not the best implementation possible.

9. You need to know about the postfix notation in order to answer one of these questions. (If you are not familiar with it, find the information on the Internet.)

10. There are several algorithms for this problem. Keep in mind that the words may contain multiple occurrences of the same letter.

Solutions to Exercises 1.4

1. a. Replace the ith element with the last element and decrease the array size by 1.

   b. Replace the ith element with a special symbol that cannot be a value of the array's element (e.g., 0 for an array of positive numbers) to mark the ith position as empty. (This method is sometimes called the "lazy deletion".)

2. a. Use binary search (see Section 4.4 if you are not familiar with this algorithm).

   b. When searching in a sorted linked list, stop as soon as an element greater than or equal to the search key is encountered.

3. a.

								d		
$push(a)$		$push(b)$	b	pop		$push(c)$	c	$push(d)$	c	pop	c
	a		a		a		a		a		a

   b.

$enqueue(a)$	$enqueue(b)$	$dequeue$	$enqueue(c)$	$enqueue(d)$	$dequeue$
a	ab	b	bc	bcd	cd

4. a. For the adjacency matrix representation:

   i. A graph is complete if and only if all the elements of its adjacency matrix except those on the main diagonal are equal to 1, i.e., $A[i, j] = 1$ for every $1 \leq i, j \leq n$, $i \neq j$.

   ii. A graph has a loop if and only if its adjacency matrix has an element equal to 1 on its main diagonal, i.e., $A[i, i] = 1$ for some $1 \leq i \leq n$.

   iii. An (undirected, without loops) graph has an isolated vertex if and only if its adjacency matrix has an all-zero row.

   b. For the adjacency list representation:

   i. A graph is complete if and only if each of its linked lists contains all the other vertices of the graph.

   ii. A graph has a loop if and only if one of its adjacency lists contains the

vertex defining the list.

iii. An (undirected, without loops) graph has an isolated vertex if and only if one of its adjacency lists is empty.

5. The first algorithm works as follows. Mark a vertex to serve as the root of the tree, make it the root of the tree to be constructed, and initialize a stack with this vertex. Repeat the following operation until the stack becomes empty: If there is an unmarked vertex adjacent to the vertex on the top to the stack, mark the former vertex, attach it as a child of the top's vertex in the tree, and push it onto the stack; otherwise, pop the vertex off the top of the stack.

   The second algorithm works as follows. Mark a vertex to serve as the root of the tree, make it the root of the tree to be constructed, and initialize a queue with this vertex. Repeat the following operations until the queue becomes empty: If there are unmarked vertices adjacent to the vertex at the front of the queue, mark all of them, attach them as children to the front vertex in the tree, and add them to the queue; then dequeue the queue.

6. Since the height is defined as the length of the longest simple path from the tree's root to its leaf, such a pass will include no more than n vertices, which is the total number of vertices in the tree. Hence, $h \leq n - 1$.

   The binary tree of height h with the largest number of vertices is the full tree that has all its $h + 1$ levels filled with the largest number of vertices possible. The total number of vertices in such a tree is $\sum_{l=0}^{h} 2^l = 2^{h+1} - 1$. Hence, for any binary tree with n vertices and height h

$$2^{h+1} - 1 \geq n.$$

   This implies that

$$2^{h+1} \geq n + 1$$

   or, after taking binary logarithms of both hand sides and taking into account that $h + 1$ is an integer,

$$h + 1 \geq \lceil \log_2(n + 1) \rceil.$$

   Since $\lceil \log_2(n + 1) \rceil = \lfloor \log_2 n \rfloor + 1$ (see Appendix A), we finally obtain

$$h + 1 \geq \lfloor \log_2 n \rfloor + 1 \text{ or } h \geq \lfloor \log_2 n \rfloor.$$

7. a. Insertion can be implemented by adding the new item after the array's last element. Finding the largest element requires a standard scan

through the array to find its largest element. Deleting the largest element $A[i]$ can be implemented by exchanging it with the last element and decreasing the array's size by 1.

b. We will assume that the array $A[0..n-1]$ representing the priority queue is sorted in ascending order. Inserting a new item of value v can be done by scanning the sorted array, say, left to right until an element $A[j]$ $\geq v$ or the end of the array is reached. (A faster algorithm for finding a place for inserting a new element is binary search discussed in Section 4.4.) In the former case, the new item is inserted before $A[j]$ by first moving $A[n-1], ..., A[j]$ one position to the right; in the latter case, the new item is simply appended after the last element of the array. Finding the largest element is done by simply returning the value of the last element of the sorted array. Deletion of the largest element is done by decreasing the array's size by one.

c. Insertion of a new element is done by using the standard algorithm for inserting a new element in a binary search tree: recursively, the new key is inserted in the left or right subtree depending on whether it is smaller or larger than the root's key. Finding the largest element will require finding the rightmost element in the binary tree by starting at the root and following the chain of the right children until a vertex with no right subtree is reached. The key of that vertex will be the largest element in question. Deleting it can be done by making the right pointer of its parent to point to the left child of the vertex being deleted;. if the rightmost vertex has no left child, this pointer is made "null". Finally, if the rightmost vertex has no parent, i.e., if it happens to be the root of the tree, its left child becomes the new root; if there is no left child, the tree becomes empty.

8. Use a bit vector, i.e., an array on n bits in which the ith bit is 1 if the ith element of the underlying set is currently in the dictionary and 0 otherwise. The search, insertion, and deletion operations will require checking or changing a single bit in this array.

9. Use: (a) a priority queue; (b) a queue; (c) a stack (and *reverse Polish notation*—a clever way of representing arithmetical expressions without parentheses, which is usually studied in a data structures course).

10. The most straightforward solution is to search for each successive letter of the first word in the second one. If the search is successful, delete the first occurrence of the letter in the second word, stop otherwise.

    Another solution is to sort the letters of each word and then compare

them in a simple parallel scan.

We can also generate and compare "letter vectors" of the given words: $V_w[i]$ = the number of occurrences of the alphabet's ith letter in the word w. Such a vector can be generated by initializing all its components to 0 and then scanning the word and incrementing appropriate letter counts in the vector.

This file contains the exercises, hints, and solutions for Chapter 2 of the book "Introduction to the Design and Analysis of Algorithms," 3rd edition, by A. Levitin. The problems that might be challenging for at least some students are marked by $\triangleright$; those that might be difficult for a majority of students are marked by $\blacktriangleright$.

Exercises 2.1

1. For each of the following algorithms, indicate (i) a natural size metric for its inputs, (ii) its basic operation, and (iii) whether the basic operation count can be different for inputs of the same size:

   a. computing the sum of n numbers

   b. computing $n!$

   c. finding the largest element in a list of n numbers

   d. Euclid's algorithm

   e. sieve of Eratosthenes

   f. pen-and-pencil algorithm for multiplying two n-digit decimal integers

2. a. Consider the definition-based algorithm for adding two $n \times n$ matrices. What is its basic operation? How many times is it performed as a function of the matrix order n? As a function of the total number of elements in the input matrices?

   b. Answer the same questions for the definition-based algorithm for matrix multiplication.

3. Consider a variation of sequential search that scans a list to return the number of occurrences of a given search key in the list. Will its efficiency differ from the efficiency of classic sequential search?

4. a. *Glove selection* There are 22 gloves in a drawer: 5 pairs of red gloves, 4 pairs of yellow, and 2 pairs of green. You select the gloves in the dark and can check them only after a selection has been made. What is the smallest number of gloves you need to select to have at least one matching pair in the best case? in the worst case?

   b. *Missing socks* Imagine that after washing 5 distinct pairs of socks, you discover that two socks are missing. Of course, you would like to have the largest number of complete pairs remaining. Thus, you are left with 4 complete pairs in the best-case scenario and with 3 complete pairs in the worst case. Assuming that the probability of disappearance for each

of the 10 socks is the same, find the probability of the best-case scenario; the probability of the worst-case scenario; the number of pairs you should expect in the average case.

5. a.▷ Prove formula (2.1) for the number of bits in the binary representation of a positive integer.

   b.▷ Prove the alternative formula for the number of bits in the binary representation of a positive integer n:

$$b = \lceil \log_2(n+1) \rceil.$$

   c. What would be the analogous formulas for the number of decimal digits?

   d. Explain why, within the accepted analysis framework, it does not matter whether we use binary or decimal digits in measuring n's size.

6. Suggest how any sorting algorithm can be augmented in a way to make the best-case count of its key comparisons equal to just $n-1$ (n is a list's size, of course). Do you think it would be a worthwhile addition to any sorting algorithm?

7. Gaussian elimination, the classic algorithm for solving systems of n linear equations in n unknowns, requires about $\frac{1}{3}n^3$ multiplications, which is the algorithm's basic operation.

   a. How much longer should you expect Gaussian elimination to work on a system of 1000 equations versus a system of 500 equations?

   b. You are considering buying a computer that is 1000 times faster than the one you currently have. By what factor will the faster computer increase the sizes of systems solvable in the same amount of time as on the old computer?

8. For each of the following functions, indicate how much the function's value will change if its argument is increased fourfold.

   a. $\log_2 n$ b. $\sqrt{n}$ c. n d. n^2 e. n^3 f. 2^n

9. Indicate whether the first function of each of the following pairs has a smaller, same, or larger order of growth (to within a constant multiple) than the second function.

a. $n(n+1)$ and $2000n^2$

b. $100n^2$ and $0.01n^3$

c. $\log_2 n$ and $\ln n$

d. $\log_2^2 n$ and $\log_2 n^2$

e. 2^{n-1} and 2^n

f. $(n-1)!$ and $n!$

10. *Invention of chess* a. According to a well-known legend, the game of chess was invented many centuries ago in northwestern India by a certain sage. When he took his invention to his king, the king liked the game so much that he offered the inventor any reward he wanted. The inventor asked for some grain to be obtained as follows: just a single grain of wheat was to be placed on the first square of the chess board, two on the second, four on the third, eight on the fourth, and so on, until all 64 squares had been filled. If it took just 1 second to count each grain, how long would it take to count all the grain due to him?

    b. How long would it take if instead of doubling the number of grains for each square of the chessboard, the inventor asked for adding two grains?

Hints to Exercises 2.1

1. The questions are indeed as straightforward as they appear, though some of them may have alternative answers. Also, keep in mind the caveat about measuring an integer's size.

2. a. The sum of two matrices is defined as the matrix whose elements are the sums of the corresponding elements of the matrices given.

   b. Matrix multiplication requires two operations: multiplication and addition. Which of the two would you consider basic and why?

3. Will the algorithm's efficiency vary on different inputs of the same size?

4. a. Gloves are not socks: they can be right-handed and left-handed.

   b. You have only two qualitatively different outcomes possible. Count the number of ways to get each of the two.

5. a. First, prove first that if a positive decimal integer n has b digits in its binary representation, then

   $$2^{b-1} \leq n < 2^b.$$

   Then, take logarithms to base 2 of the terms in this inequality.

   b. The proof is similar to the proof of formula (2.1).

   c. The formula will be the same, with just one small adjustment to account for the different radix.

   d. How can we switch from one logarithm base to another?

6. Insert a verification of whether the problem is already solved.

7. A similar question was investigated in the section.

8. Use either the difference between or the ratio of $f(4n)$ and $f(n)$, whichever is more convenient for getting a compact answer. If it is possible, try to get an answer that does not depend on n.

9. If necessary, simplify the functions in question to single out terms defining their orders of growth to within a constant multiple. (We will discuss formal methods for answering such questions in the next section; however, these questions can be answered without knowledge of such methods.)

10. a. Use the formula $\sum_{i=0}^{n} 2^i = 2^{n+1} - 1$.

    b. Use the formula for the sum of the first n odd numbers or the formula for the sum of arithmetic progression.

Solutions to Exercises 2.1

1. The answers are as follows.

   a. (i) n; (ii) addition of two numbers; (iii) no

   b. (i) the magnitude of n, i.e., the number of bits in its binary representation; (ii) multiplication of two integers; (iii) no

   c. (i) n; (ii) comparison of two numbers; (iii) no (for the standard list scanning algorithm)

   d. (i) either the magnitude of the larger of two input numbers, or the magnitude of the smaller of two input numbers, or the sum of the magnitudes of two input numbers; (ii) modulo division; (iii) yes

   e. (i) the magnitude of n, i.e., the number of bits in its binary representation; (ii) elimination of a number from the list of remaining candidates to be prime; (iii) no

   f. (i) n; (ii) multiplication of two digits; (iii) no

2. a. Addition of two numbers. It's performed n^2 times (once for each of n^2 elements in the matrix being computed). .Since the total number of elements in two given matrices is $N = 2n^2$, the total number of additions can also be expressed as $n^2 = N/2$.

   b. Since on most computers multiplication takes longer than addition, multiplication is a better choice for being considered the basic operation of the standard algorithm for matrix multiplication. Each of n^2 elements of the product of two n-by-n matrices is computed as the scalar (dot) product of two vectors of size n, which requires n multiplications. The total number of multiplications is $n \cdot n^2 = n^3 = (N/2)^{3/2}$.

3. This algorithm will always make n key comparisons on every input of size n, whereas this number may vary between n and 1 for the classic version of sequential search.

4. a. The best-case number is, obviously, two. The worst-case number is twelve: one more than the number of gloves of one handedness.

   b. There are just two possible outcomes here: the two missing socks make a pair (the best case) and the two missing stocks do not make a pair (the worst case). The total number of different outcomes (the ways

to choose the missing socks) is $\binom{10}{2} = 45$. The number of best-case ones is 5; hence its probability is $\frac{5}{45} = \frac{1}{9}$. The number of worst-case ones is $45 - 5 = 40$; hence its probability is $\frac{40}{45} = \frac{8}{9}$. On average, you should expect $4 \cdot \frac{1}{9} + 3 \cdot \frac{8}{9} = \frac{28}{9} = 3\frac{1}{9}$ matching pairs.

5. a. The smallest positive integer that has b binary digits in its binary expansion is $1\underbrace{0...0}_{b-1}$, which is 2^{b-1}; the largest positive integer that has b binary digits in its binary expansion is $1\underbrace{1...1}_{b-1}$, which is $2^{b-1}+2^{b-2}+...+1 = 2^b - 1$. Thus,

$$2^{b-1} \leq n < 2^b.$$

Hence

$$\log_2 2^{b-1} \leq \log_2 n < \log_2 2^b$$

or

$$b - 1 \leq \log_2 n < b.$$

These inequalities imply that $b - 1$ is the largest integer not exceeding $\log_2 n$. In other words, using the definition of the floor function, we conclude that

$$b - 1 = \lfloor \log_2 n \rfloor \text{ or } b = \lfloor \log_2 n \rfloor + 1.$$

b. If $n > 0$ has b bits in its binary representation, then, as shown in part a,

$$2^{b-1} \leq n < 2^b.$$

Hence

$$2^{b-1} < n + 1 \leq 2^b$$

and therefore

$$\log_2 2^{b-1} < \log_2(n+1) \leq \log_2 2^b$$

or

$$b - 1 < \log_2(n+1) \leq b.$$

These inequalities imply that b is the smallest integer not smaller than $\log_2(n+1)$. In other words, using the definition of the ceiling function, we conclude that

$$b = \lceil \log_2(n+1) \rceil.$$

c. $B = \lfloor \log_{10} n \rfloor + 1 = \lceil \log_{10}(n+1) \rceil$.

d. $b = \lfloor \log_2 n \rfloor + 1 \approx \log_2 n = \log_2 10 \log_{10} n \approx (\log_2 10)B$, where $B =$

$\lfloor \log_{10} n \rfloor + 1$. That is, the two size metrics are about equal to within a constant multiple for large values of n.

6. Before applying a sorting algorithm, compare the adjacent elements of its input: if $a_i \leq a_{i+1}$ for every $i = 0, .., n-2$, stop. Generally, it is not a worthwhile addition because it slows down the algorithm on all but very special inputs. Note that some sorting algorithms (notably bubble sort and insertion sort, which are discussed in Sections 3.1 and 4.1, respectively) intrinsically incorporate this test in the body of the algorithm.

7. a. $\frac{T(2n)}{T(n)} \approx \frac{c_M \frac{1}{3}(2n)^3}{c_M \frac{1}{3} n^3} = 8$, where c_M is the time of one multiplication.

   b. We can estimate the running time for solving systems of order n on the old computer and that of order N on the new computer as $T_{old}(n) \approx c_M \frac{1}{3} n^3$ and $T_{new}(N) \approx 10^{-3} c_M \frac{1}{3} N^3$, respectively, where c_M is the time of one multiplication on the old computer. Replacing $T_{old}(n)$ and $T_{new}(N)$ by these estimates in the equation $T_{old}(n) = T_{new}(N)$ yields $c_M \frac{1}{3} n^3 \approx 10^{-3} c_M \frac{1}{3} N^3$ or $\frac{N}{n} \approx 10$.

8. a. $\log_2 4n - \log_2 n = (\log_2 4 + \log_2 n) - \log_2 n = 2$.

   b. $\frac{\sqrt{4n}}{\sqrt{n}} = 2$.

   c. $\frac{4n}{n} = 4$.

   d. $\frac{(4n)^2}{n^2} = 4^2$.

   e. $\frac{(4n)^3}{n^3} = 4^3$.

   f. $\frac{2^{4n}}{2^n} = 2^{3n} = (2^n)^3$.

9. a. $n(n+1) \approx n^2$ has the same order of growth (quadratic) as $2000n^2$ to within a constant multiple.

   b. $100n^2$ (quadratic) has a lower order of growth than $0.01n^3$ (cubic).

   c. Since changing a logarithm's base can be done by the formula

$$\log_a n = \log_a b \log_b n,$$

   all logarithmic functions have the same order of growth to within a constant multiple.

d. $\log_2^2 n = \log_2 n \log_2 n$ and $\log_2 n^2 = 2 \log n$. Hence $\log_2^2 n$ has a higher order of growth than $\log_2 n^2$.

e. $2^{n-1} = \frac{1}{2} 2^n$ has the same order of growth as 2^n to within a constant multiple.

f. $(n-1)!$ has a lower order of growth than $n! = (n-1)!n$.

10. a. The total number of grains due to the inventor is

$$\sum_{i=1}^{64} 2^{i-1} = \sum_{j=0}^{63} 2^j = 2^{64} - 1 \approx 1.8 \cdot 10^{19}.$$

(It is many times more than one can get by planting with grain the entire surface of the planet Earth.) If it took just one second to count each grain, the total amount of time needed to count all these grains comes to about 585 billion years, over 100 times more than the estimated age of our planet.

b. Here, the total amount of grains would have been equal to

$$1 + 3 + ... + (2 \cdot 64 - 1) = 64^2.$$

With the same speed of counting one grain per second, he would have needed less than one hour and fourteen minutes to count his modest reward.

Exercises 2.2

1. Use the most appropriate notation among O, Θ, and Ω to indicate the time efficiency class of sequential search (see Section 2.1)

   a. in the worst case.

   b. in the best case.

   c. in the average case.

2. Use the informal definitions of O, Θ, and Ω to determine whether the following assertions are true or false.

   a. $n(n+1)/2 \in O(n^3)$ b. $n(n+1)/2 \in O(n^2)$

   c. $n(n+1)/2 \in \Theta(n^3)$ d. $n(n+1)/2 \in \Omega(n)$

3. For each of the following functions, indicate the class $\Theta(g(n))$ the function belongs to. (Use the simplest $g(n)$ possible in your answers.) Prove your assertions.

   a. $(n^2+1)^{10}$ b. $\sqrt{10n^2+7n+3}$

   c. $2n\lg(n+2)^2 + (n+2)^2 \lg \frac{n}{2}$ d. $2^{n+1} + 3^{n-1}$

   e. $\lfloor \log_2 n \rfloor$

4. a. Table 2.1 contains values of several functions that often arise in analysis of algorithms. These values certainly suggest that the functions

$$\log n, \quad n, \quad n \log n, \quad n^2, \quad n^3, \quad 2^n, \quad n!$$

   are listed in increasing order of their order of growth. Do these values prove this fact with mathematical certainty?

   b. Prove that the functions are indeed listed in increasing order of their order of growth.

5. Order the following functions according to their order of growth (from the lowest to the highest):

$$(n-2)!, \quad 5\lg(n+100)^{10}, \quad 2^{2n}, \quad 0.001n^4+3n^3+1, \quad \ln^2 n, \quad \sqrt[3]{n}, \quad 3^n.$$

6. a. Prove that every polynomial of degree k, $p(n) = a_k n^k + a_{k-1}n^{k-1} + \cdots + a_0$ with $a_k > 0$, belongs to $\Theta(n^k)$.

   b. Prove that exponential functions a^n have different orders of growth for different values of base $a > 0$.

7. Prove (by using the definitions of the notations involved) or disprove (by giving a specific counterexample) the following assertions.

   a. If $t(n) \in O(g(n))$, then $g(n) \in \Omega(t(n))$.

   b. $\Theta(\alpha g(n)) = \Theta(g(n))$, where $\alpha > 0$.

   c. $\Theta(g(n)) = O(g(n)) \cap \Omega(g(n))$.

   d.▷ For any two nonnegative functions $t(n)$ and $g(n)$ defined on the set of nonnegative integers, either $t(n) \in O(g(n))$, or $t(n) \in \Omega(g(n))$, or both.

8. ▷ Prove the section's theorem for

   a. Ω notation.

   b. Θ notation.

9. We mentioned in this section that one can check whether all elements of an array are distinct by a two-part algorithm based on the array's presorting.

   a. If the presorting is done by an algorithm with the time efficiency in $\Theta(n \log n)$, what will be the time efficiency class of the entire algorithm?

   b. If the sorting algorithm used for presorting needs an extra array of size n, what will be the space efficiency class of the entire algorithm?

10. The ***range*** of a finite nonempty set of n real numbers S is defined as the difference between the largest and smallest elements of S. For each representation of S given below, describe in English an algorithm to compute the range. Indicate the time efficiency classes of these algorithms using the most appropriate notation (O, Θ, or Ω).

    a. An unsorted array

    b. A sorted array

    c. A sorted singly linked list

    d. A binary search tree

11. *Lighter or heavier?* You have $n > 2$ identical-looking coins and a two-pan balance scale with no weights. One of the coins is a fake, but you do not know whether it is lighter or heavier than the genuine coins, which all weigh the same. Design a $\Theta(1)$ algorithm to determine whether the fake coin is lighter or heavier than the others.

12. ▷ *Door in a wall* You are facing a wall that stretches infinitely in both directions. There is a door in the wall, but you know neither how far away nor in which direction. You can see the door only when you are right next to it. Design an algorithm that enables you to reach the door by walking at most $O(n)$ steps where n is the (unknown to you) number of steps between your initial position and the door. [Par95]

Hints to Exercises 2.2

1. Use the corresponding counts of the algorithm's basic operation (see Section 2.1) and the definitions of O, Θ, and Ω.

2. Establish the order of growth of $n(n+1)/2$ first and then use the informal definitions of O, Θ, and Ω. (Similar examples were given in the section.)

3. Simplify the functions given to single out the terms defining their orders of growth.

4. a. Check carefully the pertinent definitions.

   b. Compute the ratio limits of every pair of consecutive functions on the list.

5. First simplify some of the functions. Then, use the list of functions in Table 2.2 to "anchor" each of the functions given. Prove their final placement by computing appropriate limits.

6. a. You can prove this assertion either by computing an appropriate limit or by applying mathematical induction.

   b. Compute $\lim_{n\to\infty} a_1^n/a_2^n$.

7. Prove the correctness of (a), (b), and (c) by using the appropriate definitions; construct a counterexample for (d) (e.g., by constructing two functions behaving differently for odd and even values of their arguments).

8. The proof of part (a) is similar to the one given for the theorem's assertion in Section 2.2. Of course, different inequalities need to be used to bound the sum from below.

9. Follow the analysis plan used in the text when the algorithm was mentioned for the first time.

10. You may use straightforward algorithms for all the four questions asked. Use the O notation for the time efficiency class of one of them, and the Θ notation for the three others.

11. The problem can be solved in two weighings.

12. You should walk intermittently left and right from your initial position until the door is reached.

Solutions to Exercises 2.2

1. a. Since $C_{worst}(n) = n$, $C_{worst}(n) \in \Theta(n)$.

   b. Since $C_{best}(n) = 1$, $C_{best}(1) \in \Theta(1)$.

   c. Since $C_{avg}(n) = \frac{p(n+1)}{2} + n(1-p) = (1-\frac{p}{2})n + \frac{p}{2}$ where $0 \le p \le 1$, $C_{avg}(n) \in \Theta(n)$.

2. $n(n+1)/2 \approx n^2/2$ is quadratic. Therefore

   a. $n(n+1)/2 \in O(n^3)$ is true. b. $n(n+1)/2 \in O(n^2)$ is true.

   c. $n(n+1)/2 \in \Theta(n^3)$ is false. d. $n(n+1)/2 \in \Omega(n)$ is true.

3. a. Informally, $(n^2+1)^{10} \approx (n^2)^{10} = n^{20} \in \Theta(n^{20})$ Formally,

   $$\lim_{n\to\infty} \frac{(n^2+1)^{10}}{n^{20}} = \lim_{n\to\infty} \frac{(n^2+1)^{10}}{(n^2)^{10}} = \lim_{n\to\infty} \left(\frac{n^2+1}{n^2}\right)^{10} == \lim_{n\to\infty} \left(1+\frac{1}{n^2}\right)^{10} = 1.$$

   Hence $(n^2+1)^{10} \in \Theta(n^{20})$.

   Note: An alternative proof can be based on the binomial formula and the assertion of Exercise 6a.

   b. Informally, $\sqrt{10n^2+7n+3} \approx \sqrt{10n^2} = \sqrt{10}n \in \Theta(n)$. Formally,

   $$\lim_{n\to\infty} \frac{\sqrt{10n^2+7n+3}}{n} = \lim_{n\to\infty} \sqrt{\frac{10n^2+7n+3}{n^2}} = \lim_{n\to\infty} \sqrt{10+\frac{7}{n}+\frac{3}{n^2}} = \sqrt{10}.$$

   Hence $\sqrt{10n^2+7n+3} \in \Theta(n)$.

   c. $2n\lg(n+2)^2 + (n+2)^2 \lg\frac{n}{2} = 2n2\lg(n+2) + (n+2)^2(\lg n - 1) \in \Theta(n\lg n) + \Theta(n^2\lg n) = \Theta(n^2\lg n)$.

   d. $2^{n+1} + 3^{n-1} = 2^n 2 + 3^n\frac{1}{3} \in \Theta(2^n) + \Theta(3^n) = \Theta(3^n)$.

   e. Informally, $\lfloor \log_2 n \rfloor \approx \log_2 n \in \Theta(\log n)$. Formally, by using the inequalities $x - 1 < \lfloor x \rfloor \le x$ (see Appendix A), we obtain an upper bound

   $$\lfloor \log_2 n \rfloor \le \log_2 n$$

   and a lower bound

   $$\lfloor \log_2 n \rfloor > \log_2 n - 1 \ge \log_2 n - \frac{1}{2}\log_2 n \text{ (for every } n \ge 4) = \frac{1}{2}\log_2 n.$$

   Hence $\lfloor \log_2 n \rfloor \in \Theta(\log_2 n) = \Theta(\log n)$.

4. a. The order of growth and the related notations O, Ω, and Θ deal with the asymptotic behavior of functions as n goes to infinity. Therefore no specific values of functions within a finite range of n's values, suggestive as they might be, can establish their orders of growth with mathematical certainty.

b. $\lim\limits_{n\to\infty} \frac{\log_2 n}{n} = \lim\limits_{n\to\infty} \frac{(\log_2 n)'}{(n)'} = \lim\limits_{n\to\infty} \frac{\frac{1}{n}\log_2 e}{1} = \log_2 e \lim\limits_{n\to\infty} \frac{1}{n} = 0.$

$\lim\limits_{n\to\infty} \frac{n}{n\log_2 n} = \lim\limits_{n\to\infty} \frac{1}{\log_2 n} = 0.$

$\lim\limits_{n\to\infty} \frac{n\log_2 n}{n^2} = \lim\limits_{n\to\infty} \frac{\log_2 n}{n} =$ (see the first limit of this exercise) $= 0.$

$\lim\limits_{n\to\infty} \frac{n^2}{n^3} = \lim\limits_{n\to\infty} \frac{1}{n} = 0.$

$\lim\limits_{n\to\infty} \frac{n^3}{2^n} = \lim\limits_{n\to\infty} \frac{(n^3)'}{(2^n)'} = \lim\limits_{n\to\infty} \frac{3n^2}{2^n \ln 2} = \frac{3}{\ln 2} \lim\limits_{n\to\infty} \frac{n^2}{2^n} = \frac{3}{\ln 2} \lim\limits_{n\to\infty} \frac{(n^2)'}{(2^n)'}$
$= \frac{3}{\ln 2} \lim\limits_{n\to\infty} \frac{2n}{2^n \ln 2} = \frac{6}{\ln^2 2} \lim\limits_{n\to\infty} \frac{n}{2^n} = \frac{6}{\ln^2 2} \lim\limits_{n\to\infty} \frac{(n)'}{(2^n)'}$
$= \frac{6}{\ln^2 2} \lim\limits_{n\to\infty} \frac{1}{2^n \ln 2} = \frac{6}{\ln^3 2} \lim\limits_{n\to\infty} \frac{1}{2^n} = 0.$

$\lim\limits_{n\to\infty} \frac{2^n}{n!} =$ (see Example 3 in the section) 0.

5. $(n-2)! \in \Theta((n-2)!)$, $5\lg(n+100)^{10} = 50\lg(n+100) \in \Theta(\log n)$, $2^{2n} = (2^2)^n \in \Theta(4^n)$, $0.001n^4 + 3n^3 + 1 \in \Theta(n^4)$, $\ln^2 n \in \Theta(\log^2 n)$, $\sqrt[3]{n} \in \Theta(n^{\frac{1}{3}})$, $3^n \in \Theta(3^n)$. The list of these functions ordered in increasing order of growth looks as follows:

$$5\lg(n+100)^{10}, \quad \ln^2 n, \quad \sqrt[3]{n}, \quad 0.001n^4 + 3n^3 + 1, \quad 3^n, \quad 2^{2n}, \quad (n-2)!$$

6. a. $\lim\limits_{n\to\infty} \frac{p(n)}{n^k} = \lim\limits_{n\to\infty} \frac{a_k n^k + a_{k-1} n^{k-1} + \ldots + a_0}{n^k} = \lim\limits_{n\to\infty} (a_k + \frac{a_{k-1}}{n} + \ldots + \frac{a_0}{n^k})$
$= a_k > 0.$

Hence $p(n) \in \Theta(n^k)$.

b.

$$\lim_{n\to\infty} \frac{a_1^n}{a_2^n} = \lim_{n\to\infty} \left(\frac{a_1}{a_2}\right)^n = \begin{cases} 0 & \text{if } a_1 < a_2 \quad \Leftrightarrow \quad a_1^n \in o(a_2^n) \\ 1 & \text{if } a_1 = a_2 \quad \Leftrightarrow \quad a_1^n \in \Theta(a_2^n) \\ \infty & \text{if } a_1 > a_2 \quad \Leftrightarrow \quad a_2^n \in o(a_1^n) \end{cases}$$

7. a. The assertion should be correct because it states that if the order of growth of $t(n)$ is smaller than or equal to the order of growth of $g(n)$, then

the order of growth of $g(n)$ is larger than or equal to the order of growth of $t(n)$. The formal proof is immediate, too:

$$t(n) \le cg(n) \quad \text{for all } n \ge n_0, \text{ where } c > 0,$$

implies

$$(\frac{1}{c})t(n) \le g(n) \quad \text{for all } n \ge n_0.$$

b. The assertion that $\Theta(\alpha g(n)) = \Theta(g(n))$ should be true because $\alpha g(n)$ and $g(n)$ differ just by a positive constant multiple and, hence, by the definition of Θ, must have the same order of growth. The formal proof has to show that $\Theta(\alpha g(n)) \subseteq \Theta(g(n))$ and $\Theta(g(n)) \subseteq \Theta(\alpha g(n))$. Let $f(n) \in \Theta(\alpha g(n))$; we'll show that $f(n) \in \Theta(g(n))$. Indeed,

$$f(n) \le c\alpha g(n) \quad \text{for all } n \ge n_0 \text{ (where } c > 0)$$

can be rewritten as

$$f(n) \le c_1 g(n) \quad \text{for all } n \ge n_0 \text{ (where } c_1 = c\alpha > 0),$$

i.e., $f(n) \in \Theta(g(n))$.

Let now $f(n) \in \Theta(g(n))$; we'll show that $f(n) \in \Theta(\alpha g(n))$ for $\alpha > 0$. Indeed, if $f(n) \in \Theta(g(n))$,

$$f(n) \le cg(n) \quad \text{for all } n \ge n_0 \text{ (where } c > 0)$$

and therefore

$$f(n) \le \frac{c}{\alpha} ag(n) = c_1 \alpha g(n) \quad \text{for all } n \ge n_0 \text{ (where } c_1 = \frac{c}{\alpha} > 0),$$

i.e., $f(n) \in \Theta(\alpha g(n))$.

c. The assertion is obviously correct (similar to the assertion that $a = b$ if and only if $a \le b$ and $a \ge b$). The formal proof should show that $\Theta(g(n)) \subseteq O(g(n)) \cap \Omega(g(n))$ and that $O(g(n)) \cap \Omega(g(n)) \subseteq \Theta(g(n))$, which immediately follow from the definitions of O, Ω, and Θ.

d. The assertion is false. The following pair of functions can serve as a counterexample

$$t(n) = \begin{cases} n & \text{if } n \text{ is even} \\ n^2 & \text{if } n \text{ is odd} \end{cases} \quad \text{and} \quad g(n) = \begin{cases} n^2 & \text{if } n \text{ is even} \\ n & \text{if } n \text{ is odd} \end{cases}$$

8. a. We need to prove that if $t_1(n) \in \Omega(g_1(n))$ and $t_2(n) \in \Omega(g_2(n))$, then $t_1(n) + t_2(n) \in \Omega(\max\{g_1(n),\, g_2(n)\})$.

Proof Since $t_1(n) \in \Omega(g_1(n))$, there exist some positive constant c_1 and some nonnegative integer n_1 such that

$$t_1(n) \geq c_1 g_1(n) \quad \text{for all } n \geq n_1.$$

Since $t_2(n) \in \Omega(g_2(n))$, there exist some positive constant c_2 and some nonnegative integer n_2 such that

$$t_2(n) \geq c_2 g_2(n) \quad \text{for all } n \geq n_2.$$

Let us denote $c = \min\{c_1, c_2\}$ and consider $n \geq \max\{n_1, n_2\}$ so that we can use both inequalities. Adding the two inequalities above yields the following:

$$\begin{aligned} t_1(n) + t_2(n) &\geq c_1 g_1(n) + c_2 g_2(n) \\ &\geq c g_1(n) + c g_2(n) = c[g_1(n) + g_2(n)] \\ &\geq c \max\{g_1(n), g_2(n)\}. \end{aligned}$$

Hence $t_1(n) + t_2(n) \in \Omega(\max\{g_1(n), g_2(n)\})$, with the constants c and n_0 required by the O definition being $\min\{c_1, c_2\}$ and $\max\{n_1, n_2\}$, respectively.

b. The proof follows immediately from the theorem proved in the text (the O part), the assertion proved in part (a) of this exercise (the Ω part), and the definition of Θ (see Exercise 7c).

9. a. Since the running time of the sorting part of the algorithm will still dominate the running time of the second, it's the former that will determine the time efficiency of the entire algorithm. Formally, it follows from equality

$$\Theta(n \log n) + O(n) = \Theta(n \log n),$$

whose validity is easy to prove in the same manner as that of the section's theorem.

b. Since the second part of the algorithm will use no extra space, the space efficiency class will be determined by that of the first (sorting) part. Therefore, it will be $\Theta(n)$.

10. a. Scan the array to find the maximum and minimum values among its elements and then compute the difference between them. The algorithm's time efficiency is $\Theta(n)$. Note: Although one can find both the maximum and minimum values in an n-element array with about $1.5n$ comparisons

(see the solutions to Problem 5 in Exercises in 2.3 and Problem 2 in Exercises 5.1), it doesn't change the linear efficiency class, of course.

b. For a sorted array, we can simply compute the difference between its first and last elements: $A[n-1] - A[0]$. The time efficiency class is obviously $\Theta(1)$.

c. The smallest element is in the first node of the list and hence its values can be obtained in constant time. The largest element is in the last node reachable only by the traversal of the entire list, which requires linear time. Computing the difference between the two values requires constant time. Hence, the time efficiency class is $\Theta(n)$.

d. The smallest (largest) element in a binary search tree is in the leftmost (rightmost) node. To reach it, one needs to start with the root and follow the chain of left-child (right-child) pointers until a node with the null left-child (right-child) pointer is reached. Depending on the structure of the tree, this chain of nodes can be between 1 and n nodes long. Hence, the time of reaching its last node will be in $O(n)$. The running time of the entire algorithm will also be linear: $O(n) + O(n) + \Theta(1) = O(n)$.

11. The puzzle can be solved in two weighings as follows. Start by taking aside one coin if n is odd and two coins if n is even. After that divide the remaining even number of coins into two equal-size groups and put them on the opposite pans of the scale. If they weigh the same, all these coins are genuine and the fake coin is among the coins set aside. So we can weigh the set aside group of one or two coins against the same number of genuine coins: if the former weighs less, the fake coin is lighter, otherwise, it is heavier. If the first weighing does not result in a balance, take the lighter group and, if the number of coins in it is odd, add to it one of the coins initially set aside (which must be genuine). Divide all these coins into two equal-size groups and weigh them. If they weigh the same, all these coins are genuine and therefore the fake coin is heavier; otherwise, they contain the fake, which is lighter.
Note: The puzzle provides a very rare example of a problem that can be solved in the same number of basic operations (namely, two weighings) irrespective of how large the problem's instance (here, the number of coins) is. Of course, had we considered putting one coin on the scale as the algorithm's basic operation, the algorithm's efficiency would have been in $\Theta(n)$ instead of $\Theta(1)$.

12. The key idea here is to walk intermittently right and left going each time exponentially farther from the initial position. A simple implementation of this idea is to do the following until the door is reached: For $i = 0, 1, ...,$ make 2^i steps to the right, return to the initial position, make 2^i steps to the left, and return to the initial position again. Let $2^{k-1} < n \leq 2^k$. The

number of steps this algorithm will need to find the door can be estimated above as follows:

$$\sum_{i=0}^{k-1} 4 \cdot 2^i + 3 \cdot 2^k = 4(2^k - 1) + 3 \cdot 2^k < 7 \cdot 2^k = 14 \cdot 2^{k-1} < 14n.$$

Hence the number of steps made by the algorithm is in $O(n)$. (Note: It is not difficult to improve the multiplicative constant with a better algorithm.)

Exercises 2.3

1. Compute the following sums.

   a. $1 + 3 + 5 + 7 + \cdots + 999$

   b. $2 + 4 + 8 + 16 + \cdots + 1024$

   c. $\sum_{i=3}^{n+1} 1$ d. $\sum_{i=3}^{n+1} i$ e. $\sum_{i=0}^{n-1} i(i+1)$

   f. $\sum_{j=1}^{n} 3^{j+1}$ g. $\sum_{i=1}^{n} \sum_{j=1}^{n} ij$ h. $\sum_{i=0}^{n-1} 1/i(i+1)$

2. Find the order of growth of the following sums.

   a. $\sum_{i=0}^{n-1} (i^2+1)^2$ b. $\sum_{i=2}^{n-1} \lg i^2$

   c. $\sum_{i=1}^{n} (i+1)2^{i-1}$ d. $\sum_{i=0}^{n-1} \sum_{j=0}^{i-1} (i+j)$

   Use the $\Theta(g(n))$ notation with the simplest function $g(n)$ possible.

3. The sample variance of n measurements $x_1, x_2, ..., x_n$ can be computed as

$$\frac{\sum_{i=1}^{n}(x_i - \bar{x})^2}{n-1} \text{ where } \bar{x} = \frac{\sum_{i=1}^{n} x_i}{n}$$

   or

$$\frac{\sum_{i=1}^{n} x_i^2 - (\sum_{i=1}^{n} x_i)^2/n}{n-1}.$$

   Find and compare the number of divisions, multiplications, and additions/subtractions (additions and subtractions are usually bunched together) that are required for computing the variance according to each of these formulas.

4. Consider the following algorithm.

   Algorithm *Mystery(n)*
   //Input: A nonnegative integer n
   $S \leftarrow 0$
   for $i \leftarrow 1$ **to** n **do**
   $\quad S \leftarrow S + i * i$
   return S

   a. What does this algorithm compute?

   b. What is its basic operation?

   c. How many times is the basic operation executed?

d. What is the efficiency class of this algorithm?

e. Suggest an improvement, or a better algorithm altogether, and indicate its efficiency class. If you cannot do it, try to prove that, in fact, it cannot be done.

5. Consider the following algorithm.

```
Algorithm Secret(A[0..n − 1])
//Input: An array A[0..n − 1] of n real numbers
minval ← A[0];   maxval ← A[0]
for i ← 1 to n − 1 do
    if A[i] < minval
       minval ← A[i]
    if A[i] > maxval
       maxval ← A[i]
return maxval − minval
```

Answer questions a–e of Problem 4 about this algorithm.

6. Consider the following algorithm.

```
Algorithm Enigma(A[0..n − 1, 0..n − 1])
//Input: A matrix A[0..n − 1, 0..n − 1] of real numbers
for i ← 0 to n − 2 do
    for j ← i + 1 to n − 1 do
        if A[i, j] ≠ A[j, i]
            return false
return true
```

Answer the questions a–e of Problem 4 about this algorithm.

7. Improve the implementation of the matrix multiplication algorithm (see Example 3) by reducing the number of additions made by the algorithm. What effect will this change have on the algorithm's efficiency?

8. Determine the asymptotic order of growth for the total number of times all the doors are toggled in the locker doors puzzle (Problem 12 in Exercises 1.1).

9. Prove the formula

$$\sum_{i=1}^{n} i = 1 + 2 + \cdots + n = \frac{n(n+1)}{2}$$

either by mathematical induction or by following the insight of a 10-year-old schoolboy named Karl Friedrich Gauss (1777–1855) who grew up to become one of the greatest mathematicians of all times.

10. *Mental arithmetic* A 10×10 table is filled with repeating numbers on its diagonals as shown below. Calculate the total sum of the table's numbers in your head. (after [Cra07, Question 1.33])

1	2	3			···			9	10
2	3						9	10	11
3						9	10	11	
					9	10	11		
				9	10	11			
⋮			9	10	11				⋮
		9	10	11					
	9	10	11						17
9	10	11						17	18
10	11				···		17	18	19

11. Consider the following version of an important algorithm that we will study later in the book.

Algorithm $GE(A[0..n-1, 0..n])$
//Input: An $n \times (n+1)$ matrix $A[0..n-1, 0..n]$ of real numbers
for $i \leftarrow 0$ **to** $n-2$ **do**
  for $j \leftarrow i+1$ **to** $n-1$ **do**
    for $k \leftarrow i$ **to** n **do**
      $A[j,k] \leftarrow A[j,k] - A[i,k] * A[j,i]$ / $A[i,i]$
return A

a.▷ Find the time efficiency class of this algorithm.

b.▷ What glaring inefficiency does this pseudocode contain and how can it be eliminated to speed the algorithm up?

12.

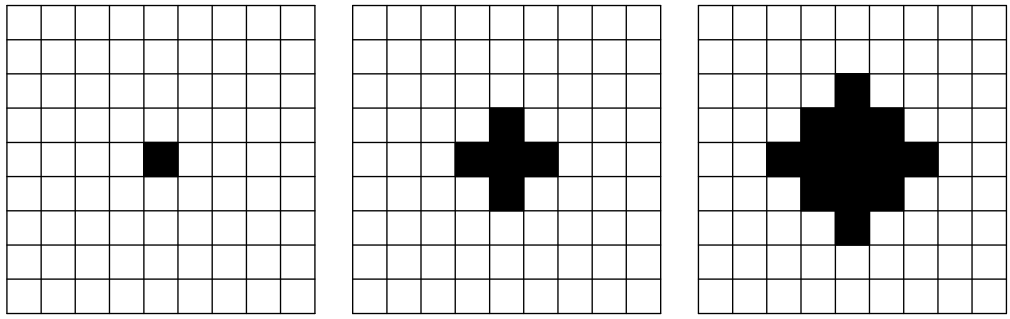

von Neumann's neighborhood How many one-by-one squares are generated by the algorithm that starts with a single square square and on each of its n iterations adds new squares all round the outside. How many one-by-one squares are generated on the nth iteration? [Gar99] (In the parlance of cellular automata theory, the answer is the number of cells in the von Neumann neighborhood of range n.) The results for $n = 0$, 1, and

2 are illustrated below.

$n = 0$ $n = 1$ $n = 2$

13. *Page numbering* Find the total number of decimal digits needed for numbering pages in a book of 1000 pages. Assume that the pages are numbered consecutively starting with 1.

Hints to Exercises 2.3

1. Use the common summation formulas and rules listed in Appendix A. You may need to perform some simple algebraic operations before applying them.

2. Find a sum among those in Appendix A that looks similar to the sum in question and try to transform the latter to the former. Note that you do not have to get a closed-end formula for a sum before establishing its order of growth.

3. Just follow the formulas in question.

4. a. Tracing the algorithm to get its output for a few small values of n (e.g., $n = 1$, 2, and 3) should help if you need it.

   b. We faced the same question for the examples discussed in the text. One of them is particularly pertinent here.

   c. Follow the plan outlined in the section.

   d. As a function of n, the answer should follow immediately from your answer to part (c). You may also want to give an answer as a function of the number of bits in the n's representation (why?).

   e. Have you not encountered this sum somewhere?

5. a. Tracing the algorithm to get its output for a few small values of n (e.g., $n = 1$, 2, and 3) should help if you need it.

   b. We faced the same question for the examples discussed in the section. One of them is particularly pertinent here.

   c. You can either follow the section's plan by setting up and computing a sum or answer the question directly. (Try to do both.)

   d. Your answer will immediately follow from the answer to part (c).

   e. Does the algorithm always have to make two comparisons on each iteration? This idea can be developed further to get a more significant improvement than the obvious one—try to do it for a four-element array and then generalize the insight. But can we hope to find an algorithm with a better than linear efficiency?

6. a. Elements $A[i, j]$ and $A[j, i]$ are symmetric with respect to the main diagonal of the matrix.

   b. There is just one candidate here.

c. You may investigate the worst case only.

d. Your answer will immediately follow from the answer to part (c).

e. Compare the problem the algorithm solves with the way it does this.

7. Computing a sum of n numbers can be done with $n-1$ additions. How many does the algorithm make in computing each element of the product matrix?

8. Set up a sum for the number of times all the doors and toggled and find its asymptotic order of growth by using some properties from Appendix A.

9. For the general step of the proof by induction, use the formula

$$\sum_{i=1}^{n} i = \sum_{i=1}^{n-1} i + n.$$

The young Gauss computed the sum $1 + 2 + \cdots + 99 + 100$ by noticing that it can be computed as the sum of 50 pairs, each with the same sum.

10. There are at least two different ways to solve this problem, which comes from a collection of Wall Street interview questions.

11. a. Setting up a sum should pose no difficulties. Using the standard summation formulas and rules will require more effort than in the previous examples, however.

b. Optimize the algorithm's innermost loop.

12. Set up a sum for the number of squares after n iterations of the algorithm and then simplify it to get a closed-form answer.

13. To derive a formula expressing the total number of digits as a function of the number of pages n, where $1 \leq n \leq 1000$, it's convenient to partition the function's domain into several natural intervals.

Solutions to Exercises 2.3

1. a. 1+3+5+7+...+999 $= \sum_{i=1}^{500}(2i\text{-}1) = \sum_{i=1}^{500} 2i\text{-}\sum_{i=1}^{500} 1 = 2\frac{500*501}{2}\text{-}500 = 250,000.$

   (Or by using the formula for the sum of odd integers: $\sum_{i=1}^{500}(2i\text{-}1) = 500^2 = 250,000.$
   Or by using the formula for the sum of the arithmetic progression with $a_1 = 1$, $a_n = 999$, and $n = 500$: $\frac{(a_1+a_n)n}{2} = \frac{(1+999)500}{2} = 250,000.$)

   b. $2+4+8+16+...+1,024 = \sum_{i=1}^{10} 2^i = \sum_{i=0}^{10} 2^i - 1 = (2^{11}-1)-1 = 2,046.$
   (Or by using the formula for the sum of the geometric series with $a = 2$, $q = 2$, and $n = 9$: $a\frac{q^{n+1}-1}{q-1} = 2\frac{2^{10}-1}{2-1} = 2,046.$)

   c. $\sum_{i=3}^{n+1} 1 = (n+1) - 3 + 1 = n - 1.$

   d. $\sum_{i=3}^{n+1} i = \sum_{i=0}^{n+1} i - \sum_{i=0}^{2} i = \frac{(n+1)(n+2)}{2} - 3 = \frac{n^2+3n-4}{2}.$

   e. $\sum_{i=0}^{n-1} i(i+1) = \sum_{i=0}^{n-1}(i^2+i) = \sum_{i=0}^{n-1} i^2 + \sum_{i=0}^{n-1} i = \frac{(n-1)n(2n-1)}{6} + \frac{(n-1)n}{2}$
   $= \frac{(n^2-1)n}{3}.$

   f. $\sum_{j=1}^{n} 3^{j+1} = 3\sum_{j=1}^{n} 3^j = 3[\sum_{j=0}^{n} 3^j - 1] = 3[\frac{3^{n+1}-1}{3-1} - 1] = \frac{3^{n+2}-9}{2}.$

   g. $\sum_{i=1}^{n}\sum_{j=1}^{n} ij = \sum_{i=1}^{n} i \sum_{j=1}^{n} j = \sum_{i=1}^{n} i\frac{n(n+1)}{2} = \frac{n(n+1)}{2}\sum_{i=1}^{n} i = \frac{n(n+1)}{2}\frac{n(n+1)}{2}$
   $= \frac{n^2(n+1)^2}{4}.$

   h. $\sum_{i=1}^{n} 1/i(i+1) = \sum_{i=1}^{n}(\frac{1}{i} - \frac{1}{i+1})$
   $= (\frac{1}{1} - \frac{1}{2}) + (\frac{1}{2} - \frac{1}{3}) + ... + (\frac{1}{n-1} - \frac{1}{n}) + (\frac{1}{n} - \frac{1}{n+1}) = 1 - \frac{1}{n+1} = \frac{n}{n+1}.$
   (This is a special case of the so-called *telescoping series*—see Appendix A—$\sum_{i=l}^{u}(a_i - a_{i-1}) = a_u - a_{l-1}$.)

2. a. $\sum_{i=0}^{n-1}(i^2+1)^2 = \sum_{i=0}^{n-1}(i^4+2i^2+1) = \sum_{i=0}^{n-1} i^4 + 2\sum_{i=0}^{n-1} i^2 + \sum_{i=0}^{n-1} 1$
   $\in \Theta(n^5) + \Theta(n^3) + \Theta(n) = \Theta(n^5)$ (or just $\sum_{i=0}^{n-1}(i^2+1)^2 \approx \sum_{i=0}^{n-1} i^4 \in \Theta(n^5)$).

   b. $\sum_{i=2}^{n-1} \log_2 i^2 = \sum_{i=2}^{n-1} 2\log_2 i = 2\sum_{i=2}^{n-1} \log_2 i = 2\sum_{i=1}^{n} \log_2 i - 2\log_2 n$
   $\in 2\Theta(n\log n) - \Theta(\log n) = \Theta(n\log n).$

c. $\sum_{i=1}^{n}(i+1)2^{i-1} = \sum_{i=1}^{n} i2^{i-1} + \sum_{i=1}^{n} 2^{i-1} = \frac{1}{2}\sum_{i=1}^{n} i2^i + \sum_{j=0}^{n-1} 2^j$
$\in \Theta(n2^n) + \Theta(2^n) = \Theta(n2^n)$ (or $\sum_{i=1}^{n}(i+1)2^{i-1} \approx \frac{1}{2}\sum_{i=1}^{n} i2^i \in \Theta(n2^n)$).

d. $\sum_{i=0}^{n-1}\sum_{j=0}^{i-1}(i+j) = \sum_{i=0}^{n-1}[\sum_{j=0}^{i-1} i + \sum_{j=0}^{i-1} j] = \sum_{i=0}^{n-1}[i^2 + \frac{(i-1)i)}{2}] = \sum_{i=0}^{n-1}[\frac{3}{2}i^2 - \frac{1}{2}i]$
$= \frac{3}{2}\sum_{i=0}^{n-1} i^2 - \frac{1}{2}\sum_{i=0}^{n-1} i \in \Theta(n^3) - \Theta(n^2) = \Theta(n^3)$.

3. For the first formula: $D(n) = 2$, $M(n) = n$, $A(n) + S(n) = [(n-1) + (n-1)] + (n+1) = 3n - 1$.

   For the second formula: $D(n) = 2$, $M(n) = n + 1$, $A(n) + S(n) = [(n-1) + (n-1)] + 2 = 2n$.

4. a. Computes $S(n) = \sum_{i=1}^{n} i^2$.

   b. Multiplication (or, if multiplication and addition are assumed to take the same amount of time, either of the two).

   c. $C(n) = \sum_{i=1}^{n} 1 = n$.

   d. $C(n) = n \in \Theta(n)$. Since the number of bits $b = \lfloor \log_2 n \rfloor + 1 \approx \log_2 n$ and hence $n \approx 2^b$, $C(n) \approx 2^b \in \Theta(2^b)$.

   e. Use the formula $\sum_{i=1}^{n} i^2 = \frac{n(n+1)(2n+1)}{6}$ to compute the sum in $\Theta(1)$ time (which assumes that the time of arithmetic operations stay constant irrespective of the size of the operations' operands).

5. a. Computes the range, i.e., the difference between the array's largest and smallest elements.

   b. An element comparison.

   c. $C(n) = \sum_{i=1}^{n-1} 2 = 2(n-1)$.

   d. $\Theta(n)$.

   e. An obvious improvement for some inputs (but not for the worst case) is to replace the two if-statements by the following one:

   if $A[i] < minval$ $minval \leftarrow A[i]$

else if $A[i] > maxval$ $maxval \leftarrow A[i]$.

Another improvement, both more subtle and substantial, is based on the observation that it is more efficient to update the minimum and maximum values seen so far not for each element but for a pair of two consecutive elements. If two such elements are compared with each other first, the updates will require only two more comparisons for the total of three comparisons per pair. Note that the same improvement can be obtained by a divide-and-conquer algorithm (see Problem 2 in Exercises 5.1).

6. a. The algorithm returns "true" if its input matrix is symmetric and "false" if it is not.

   b. Comparison of two matrix elements.

   c. $C_{worst}(n) = \sum_{i=0}^{n-2} \sum_{j=i+1}^{n-1} 1 = \sum_{i=0}^{n-2} [(n-1) - (i+1) + 1)$
   $= \sum_{i=0}^{n-2} (n-1-i) = (n-1) + (n-2) + ... + 1 = \frac{(n-1)n}{2}$.

   d. Quadratic: $C_{worst}(n) \in \Theta(n^2)$ (or $C(n) \in O(n^2)$).

   e. The algorithm is optimal because any algorithm that solves this problem must, in the worst case, compare $(n-1)n/2$ elements in the upper-triangular part of the matrix with their symmetric counterparts in the lower-triangular part, which is all this algorithm does.

7. Replace the body of the j loop by the following fragment:

   $C[i,j] \leftarrow A[i,0] * B[0,j]$
   for $k \leftarrow 1$ **to** $n-1$ **do**
   $\quad C[i,j] \leftarrow C[i,j] + A[i,k] * B[k,j]$

   This will decrease the number of additions from n^3 to $n^3 - n^2$, but the number of multiplications will still be n^3. The algorithm's efficiency class will remain cubic.

8. Let $T(n)$ be the total number of times all the doors are toggled. The problem statement implies that

$$T(n) = \sum_{i=1}^{n} \lfloor n/i \rfloor.$$

   Since $x - 1 < \lfloor x \rfloor \leq x$ and $\sum_{i=1}^{n} 1/i \approx \ln n + \gamma$, where $\gamma = 0.5772...$(see

Appendix A),

$$T(n) \leq \sum_{i=1}^{n} n/i = n \sum_{i=1}^{n} 1/i \approx n(\ln n + \gamma) \in \Theta(n \log n).$$

Similarly,

$$T(n) > \sum_{i=1}^{n} (n/i - 1) = n \sum_{i=1}^{n} 1/i - \sum_{i=1}^{n} 1 \approx n(\ln n + \gamma) - n \in \Theta(n \log n).$$

This implies that $T(n) \in \Theta(n \log n)$.

Note: Alternatively, we could use the formula for approximating sums by definite integrals (see Appendix A):

$$T(n) \leq \sum_{i=1}^{n} n/i = n(1+\sum_{i=2}^{n} 1/i) \leq n(1+\int_1^n \frac{1}{x} dx) = n(1+\ln n) \in \Theta(n \log n)$$

and

$$T(n) > \sum_{i=1}^{n} (n/i-1) = n \sum_{i=1}^{n} 1/i - \sum_{i=1}^{n} 1 \geq n \int_1^{n+1} \frac{1}{x} dx - n = n \ln(n+1) - n \in \Theta(n \log n).$$

9. Here is a proof by mathematical induction that $\sum\limits_{i=1}^{n} i = \frac{n(n+1)}{2}$ for every positive integer n.
(i) Basis step: For $n = 1$, $\sum\limits_{i=1}^{n} i = \sum\limits_{i=1}^{1} i = 1$ and $\left.\frac{n(n+1)}{2}\right|_{n=1} = \frac{1(1+1)}{2} = 1$.
(ii) Inductive step: Assume that $\sum\limits_{i=1}^{n} i = \frac{n(n+1)}{2}$ for a positive integer n.
We need to show that then $\sum\limits_{i=1}^{n+1} i = \frac{(n+1)(n+2)}{2}$. This is obtained as follows:
$\sum\limits_{i=1}^{n+1} i = \sum\limits_{i=1}^{n} i + (n+1) = \frac{n(n+1)}{2} + (n+1) = \frac{n(n+1)+2(n+1)}{2} = \frac{(n+1)(n+2)}{2}$.

The young Gauss computed the sum

$$1 + 2 + \cdots + 99 + 100$$

by noticing that it can be computed as the sum of 50 pairs, each with the sum 101:

$$1 + 100 = 2 + 99 = ... = 50 + 51 = 101.$$

Hence the entire sum is equal to $50 \cdot 101 = 5,050$. (The well-known historic anecdote claims that his teacher gave this assignment to a class to keep

the class busy.) The Gauss idea can be easily generalized to an arbitrary n by adding

$$S(n) = 1 + 2 + \cdots + (n-1) + n$$

and

$$S(n) = n + (n-1) + \cdots + 2 + 1$$

to obtain

$$2S(n) = (n+1)n \text{ and hence } S(n) = \frac{n(n+1)}{2}.$$

10. The object here is to compute (in one's head) the sum of the numbers in the table below:

1	2	3			$\cdots$			9	10
2	3						9	10	11
3						9	10	11	
					9	10	11		
				9	10	11			
$\vdots$			9	10	11				$\vdots$
		9	10	11					
	9	10	11						17
9	10	11						17	18
10	11				$\cdots$		17	18	19

The first method is based on the observation that the sum of any two numbers in the squares symmetric with respect to the diagonal connecting the lower left and upper right corners is equal to 20: 1+19, 2+18, 2+18, and so on. So, since there are (10·10-10)/2 = 45 such pairs (we subtracted the number of the squares on that diagonal from the total number of squares), the sum of the numbers outside that diagonal is equal to 20·45 = 900. With 10·10 = 100 on the diagonal, the total sum is equal to 900 + 100 = 1000.

The second method computes the sum row by row (or column by column). The sum in the first row is equal to 10·11/2 = 55 according to formula (S2). The sum of the numbers in second row is 55 + 10 since each of the numbers is larger by 1 than their counterparts in the row above. The same is true for all the other rows as well. Hence the total sum is equal to 55 + (55+10) + (55+20) + ...+ (55+90) = 55·10 + (10+20+...+90) =

55·10 + 10·(1+2+...+9) = 55·10 + 10·45 =1000.

Note that the first method uses the same trick Carl Gauss presumably used to find the sum of the first hundred integers (Problem 9 in Exercises 2.3). We also used this formula (twice, in fact) in the second solution to the problem.

11. a. The number of multiplications $M(n)$ and the number of divisions $D(n)$ made by the algorithm are given by the same sum:

$$\begin{aligned}
M(n) &= D(n) = \sum_{i=0}^{n-2}\sum_{j=i+1}^{n-1}\sum_{k=i}^{n} 1 = \sum_{i=0}^{n-2}\sum_{j=i+1}^{n-1}(n-i+1) = \\
&= \sum_{i=0}^{n-2}(n-i+1)(n-1-(i+1)+1) = \sum_{i=0}^{n-2}(n-i+1)(n-i-1) \\
&= (n+1)(n-1)+n(n-2)+...+3*1 \\
&= \sum_{j=1}^{n-1}(j+2)j = \sum_{j=1}^{n-1} j^2 + \sum_{j=1}^{n-1} 2j = \frac{(n-1)n(2n-1)}{6} + 2\frac{(n-1)n}{2} \\
&= \frac{n(n-1)(2n+5)}{6} \approx \frac{1}{3}n^3 \in \Theta(n^3).
\end{aligned}$$

b. The inefficiency is the repeated evaluation of the ratio $A[j,i]$ / $A[i,i]$ in the algorithm's innermost loop, which, in fact, does not change with the loop variable k. Hence, this *loop invariant* can be computed just once before entering this loop: $temp \leftarrow A[j,i]$ / $A[i,i]$; the innermost loop is then changed to

$$A[j,k] \leftarrow A[j,k] - A[i,k] * temp.$$

This change eliminates the most expensive operation of the algorithm, the division, from its innermost loop. The running time gain obtained by this change can be estimated as follows:

$$\frac{T_{old}(n)}{T_{new}(n)} \approx \frac{c_M\frac{1}{3}n^3 + c_D\frac{1}{3}n^3}{c_M\frac{1}{3}n^3} = \frac{c_M + c_D}{c_M} = \frac{c_D}{c_M} + 1,$$

where c_D and c_M are the time for one division and one multiplication, respectively.

12. The answer can be obtained by a straightforward evaluation of the sum

$$2\sum_{i=1}^{n}(2i-1) + (2n+1) = 2n^2 + 2n + 1.$$

(One can also get the closed-form answer by noting that the cells on the alternating diagonals of the von Neumann neighborhood of range n compose two squares of sizes $n+1$ and n, respectively.)

13. Let $D(n)$ be the total number of decimal digits in the first n positive integers (book pages). The first nine numbers are one-digit, therefore $D(n) = n$ for $1 \leq n \leq 9$. The next 90 numbers from 10 to 99 inclusive are two-digits. Hence

$$D(n) = 9 + 2(n - 9) \text{ for } 10 \leq n \leq 99.$$

The maximal value of $D(n)$ for this range is $D(99) = 189$. Further, there are 900 three-digit decimals, which leads to the formula

$$D(n) = 189 + 3(n - 99) \text{ for } 100 \leq n \leq 999.$$

The maximal value of $D(n)$ for this range is $D(999) = 2889$. Adding four digits for page 1000, we obtain $D(1000) = 2893$.

Exercises 2.4

1. Solve the following recurrence relations.

   a. $x(n) = x(n-1) + 5 \quad \text{for } n > 1, \quad x(1) = 0$

   b. $x(n) = 3x(n-1) \quad \text{for } n > 1, \quad x(1) = 4$

   c. $x(n) = x(n-1) + n \quad \text{for } n > 0, \quad x(0) = 0$

   d. $x(n) = x(n/2) + n \quad \text{for } n > 1, \quad x(1) = 1 \quad (\text{solve for } n = 2^k)$

   e. $x(n) = x(n/3) + 1 \quad \text{for } n > 1, \quad x(1) = 1 \quad (\text{solve for } n = 3^k)$

2. Set up and solve a recurrence relation for the number of calls made by $F(n)$, the recursive algorithm for computing $n!$.

3. Consider the following recursive algorithm for computing the sum of the first n cubes: $S(n) = 1^3 + 2^3 + \cdots + n^3$.

   Algorithm $S(n)$
   //Input: A positive integer n
   //Output: The sum of the first n cubes
   if $n = 1$ **return** 1
   else return $S(n-1) + n * n * n$

   a. Set up and solve a recurrence relation for the number of times the algorithm's basic operation is executed.

   b. How does this algorithm compare with the straightforward nonrecursive algorithm for computing this function?

4. Consider the following recursive algorithm.

   Algorithm $Q(n)$
   //Input: A positive integer n
   if $n = 1$ **return** 1
   else return $Q(n-1) + 2 * n - 1$

   a. Set up a recurrence relation for this function's values and solve it to determine what this algorithm computes.

   b. Set up a recurrence relation for the number of multiplications made by this algorithm and solve it.

   c. Set up a recurrence relation for the number of additions/subtractions made by this algorithm and solve it.

5. *Tower of Hanoi* a. In the original version of the Tower of Hanoi puzzle, as it was published by Edouard Lucas, a French mathematician, in the 1890s, the world will end after 64 disks have been moved from a mystical Tower of Brahma. Estimate the number of years it will take if monks could move one disk per minute. (Assume that monks do not eat, sleep, or die.)

   b. How many moves are made by the ith largest disk ($1 \leq i \leq n$) in this algorithm?

   c. Find a nonrecursive algorithm for the Tower of Hanoi puzzle and implement it in the language of your choice.

6. $\triangleright$ *Restricted Tower of Hanoi* Consider the version of the Tower of Hanoi puzzle in which n disks have to be moved from peg A to peg C using peg B so that any move should either place a disk on peg B or move a disk from that peg. (Of course, the prohibition of placing a larger disk on top of a smaller one remains in place, too.) Design a recursive algorithm for this problem and find the number of moves made by it.

7. $\triangleright$ a. Prove that the exact number of additions made by the recursive algorithm *BinRec(*n) for an arbitrary positive integer n is $\lfloor \log_2 n \rfloor$.

   b. Set up a recurrence relation for the number of additions made by the nonrecursive version of this algorithm (see Section 2.3, Example 4) and solve it.

8. a. Design a recursive algorithm for computing 2^n for any nonnegative integer n that is based on the formula: $2^n = 2^{n-1} + 2^{n-1}$.

   b. Set up a recurrence relation for the number of additions made by the algorithm and solve it.

   c. Draw a tree of recursive calls for this algorithm and count the number of calls made by the algorithm.

   d. Is it a good algorithm for solving this problem?

9. Consider the following recursive algorithm.

Algorithm *Riddle*($A[0..n-1]$)
//Input: An array $A[0..n-1]$ of real numbers
if $n = 1$ **return** $A[0]$
else *temp* $\leftarrow$ *Riddle*($A[0..n-2]$)
    if *temp* $\leq A[n-1]$ **return** *temp*
    else return $A[n-1]$

a. What does this algorithm compute?

b. Set up a recurrence relation for the algorithm's basic operation count and solve it.

10. Consider the following algorithm to check whether a graph defined by its adjacency matrix is complete.

Algorithm *GraphComplete*$(A[0..n-1, 0..n-1])$

//Input: Adjacency matrix $A[0..n-1, 0..n-1])$ of an undirected graph G with $n \geq 1$ vertices
//Output: 1 (true) if G is complete and 0 (false) otherwise
if $n = 1$ **return** 1 //one-vertex graph is complete by definition
else
if **not** *GraphComplete*$(A[0..n-2, 0..n-2])$ **return** 0
else for $j \leftarrow 0$ **to** $n-2$ **do**
if $A[n-1, j] = 0$ **return** 0
return 1

What is the algorithm's efficiency class in the worst case?

11. The determinant of an $n \times n$ matrix

$$A = \begin{bmatrix} a_{0\ 0} & a_{0\ n-1} \\ a_{1\ 0} & a_{1\ n-1} \\ \vdots & \\ a_{n-1\ 0} & a_{n-1\ n-1} \end{bmatrix},$$

denoted $\det A$, can be defined as a_{00} for $n = 1$ and, for $n > 1$, by the recursive formula

$$\det A = \sum_{j=0}^{n-1} s_j a_{0\ j} \det A_j,$$

where s_j is $+1$ if j is even and -1 if j is odd, $a_{0\ j}$ is the element in row 0 and column j, and A_j is the $(n-1) \times (n-1)$ matrix obtained from matrix A by deleting its row 0 and column j.

a.▷ Set up a recurrence relation for the number of multiplications made by the algorithm implementing this recursive definition.

b.▷ Without solving the recurrence, what can you say about the solution's order of growth as compared to $n!$?

12. *von Neumann's neighborhood revisited* Find the number of cells in the von Neumann neighborhood of range n (Problem 12 in Exercises 2.3) by setting up and solving a recurrence relation.

13. *Frying hamburgers* There are n hamburgers to be fried on a small grill that can hold only two hamburgers at a time. Each hamburger has to be fried on both sides; frying one side of a hamburger takes one minute, regardless of whether one or two hamburgers are fried at the same time. Consider the following recursive algorithm for executing this task. If $n \leq 2$, fry the hamburger (or the two hamburgers together if $n = 2$) on each side. If $n > 2$, fry two hamburgers together on each side and then fry the remaining $n - 2$ hamburgers by the same algorithm.

    a. Set up and solve the recurrence for the amount of time this algorithm needs to fry n hamburgers.

    b. Explain why this algorithm does *not* fry the hamburgers in the minimum amount of time for all $n > 0$.

    c. Give a correct recursive algorithm that executes the task in the minimum amount of time for all $n > 0$ and find a closed-form formula for the minimum amount of time.

14. $\triangleright$ *Celebrity problem* A celebrity among a group of n people is a person who knows nobody but is known by everybody else. The task is to identify a celebrity by only asking questions to people of the form: "Do you know him/her?" Design an efficient algorithm to identify a celebrity or determine that the group has no such person. How many questions does your algorithm need in the worst case? [Man89]

Hints to Exercises 2.4

1. Each of these recurrences can be solved by the method of backward substitutions.

2. The recurrence relation in question is almost identical to the recurrence relation for the number of multiplications, which was set up and solved in the section.

3. a. The question is similar to that about the efficiency of the recursive algorithm for computing $n!$.

   b. Write a pseudocode for the nonrecursive algorithm and determine its efficiency.

4. a. Note that you are asked here about a recurrence for the function's values, not about a recurrence for the number of times its operation is executed. Just follow the pseudocode to set it up. It is easier to solve this recurrence by *forward* substitutions (see Appendix B).

   b. This question is very similar to one we have already discussed.

   c. You may want to include the substraction needed to decrease n.

5. a. Use the formula for the number of disk moves derived in the section.

   b. Solve the problem for 3 disks to investigate the number of moves made by each of the disks. Then generalize the observations and prove their validity for the general case of n disks.

6. The required algorithm and the method of its analysis are similar to those of the classic version of the puzzle. Because of the additional constraint, more than two smaller instances of the puzzle need to be solved here.

7. a. Consider separately the cases of even and odd values of n and show that for both of them $\lfloor \log_2 n \rfloor$ satisfies the recurrence relation and its initial condition.

   b. Just follow the algorithm's pseudocode.

8. a. Use the formula $2^n = 2^{n-1} + 2^{n-1}$ without simplifying it; do not forget to provide a condition for stopping your recursive calls.

   b. A similar algorithm was investigated in Section 2.4.

   c. A similar question was investigated in Section 2.4.

   d. A bad efficiency class of an algorithm by itself does not mean that

the algorithm is bad. For example, the classic algorithm for the Tower of Hanoi puzzle is optimal despite its exponential-time efficiency. Therefore, a claim that a particular algorithm is not good requires a reference to a better one.

9. a. Tracing the algorithm for $n = 1$ and $n = 2$ should help.

   b. It is very similar to one of the examples discussed in the section.

10. Get the basic operation count either by solving a recurrence relation or by computing directly the number of the adjacency matix elements the algorithm checks in the worst case.

11. a. Use the definition's formula to get the recurrence relation for the number of multiplications made by the algorithm.

    b. Investigate the right-hand side of the recurrence relation. Computing the first few values of $M(n)$ may be helpful, too.

12. You might want to use the neighborhood's symmetry to obtain a simple formula for the number of squares added to the neighborhood on the nth iteration of the algorithm.

13. The minimum amount of time needed to fry three hamburgers is smaller than four minutes.

14. Solve first a simpler version in which a celebrity must be present.

Solutions to Exercises 2.4

1. a. $x(n) = x(n-1) + 5 \quad \text{for } n > 1, \quad x(1) = 0$

$$\begin{aligned} x(n) &= x(n-1) + 5 \\ &= [x(n-2) + 5] + 5 = x(n-2) + 5 \cdot 2 \\ &= [x(n-3) + 5] + 5 \cdot 2 = x(n-3) + 5 \cdot 3 \\ &= ... \\ &= x(n-i) + 5 \cdot i \\ &= ... \\ &= x(1) + 5 \cdot (n-1) = 5(n-1). \end{aligned}$$

Note: The solution can also be obtained by using the formula for the n term of the arithmetical progression:

$$x(n) = x(1) + d(n-1) = 0 + 5(n-1) = 5(n-1).$$

b. $x(n) = 3x(n-1) \quad \text{for } n > 1, \quad x(1) = 4$

$$\begin{aligned} x(n) &= 3x(n-1) \\ &= 3[3x(n-2)] = 3^2 x(n-2) \\ &= 3^2[3x(n-3)] = 3^3 x(n-3) \\ &= ... \\ &= 3^i x(n-i) \\ &= ... \\ &= 3^{n-1} x(1) = 4 \cdot 3^{n-1}. \end{aligned}$$

Note: The solution can also be obtained by using the formula for the n term of the geometric progression:

$$x(n) = x(1)q^{n-1} = 4 \cdot 3^{n-1}.$$

c. $x(n) = x(n-1) + n \quad \text{for } n > 0, \quad x(0) = 0$

$$\begin{aligned} x(n) &= x(n-1) + n \\ &= [x(n-2) + (n-1)] + n = x(n-2) + (n-1) + n \\ &= [x(n-3) + (n-2)] + (n-1) + n = x(n-3) + (n-2) + (n-1) + n \\ &= ... \\ &= x(n-i) + (n-i+1) + (n-i+2) + \cdots + n \\ &= ... \\ &= x(0) + 1 + 2 + \cdots + n = \frac{n(n+1)}{2}. \end{aligned}$$

d. $x(n) = x(n/2) + n \quad \text{for } n > 1, \quad x(1) = 1 \quad (\text{solve for } n = 2^k)$

$$\begin{aligned}
x(2^k) &= x(2^{k-1}) + 2^k \\
&= [x(2^{k-2}) + 2^{k-1}] + 2^k = x(2^{k-2}) + 2^{k-1} + 2^k \\
&= [x(2^{k-3}) + 2^{k-2}] + 2^{k-1} + 2^k = x(2^{k-3}) + 2^{k-2} + 2^{k-1} + 2^k \\
&= ... \\
&= x(2^{k-i}) + 2^{k-i+1} + 2^{k-i+2} + \cdots + 2^k \\
&= ... \\
&= x(2^{k-k}) + 2^1 + 2^2 + \cdots + 2^k = 1 + 2^1 + 2^2 + \cdots + 2^k \\
&= 2^{k+1} - 1 = 2 \cdot 2^k - 1 = 2n - 1.
\end{aligned}$$

e. $x(n) = x(n/3) + 1 \quad \text{for } n > 1, \quad x(1) = 1 \quad (\text{solve for } n = 3^k)$

$$\begin{aligned}
x(3^k) &= x(3^{k-1}) + 1 \\
&= [x(3^{k-2}) + 1] + 1 = x(3^{k-2}) + 2 \\
&= [x(3^{k-3}) + 1] + 2 = x(3^{k-3}) + 3 \\
&= ... \\
&= x(3^{k-i}) + i \\
&= ... \\
&= x(3^{k-k}) + k = x(1) + k = 1 + \log_3 n.
\end{aligned}$$

2. $C(n) = C(n-1) + 1, \quad C(0) = 1$ (there is a call but no multiplications when $n = 0$).

$$\begin{aligned}
C(n) &= C(n-1) + 1 = [C(n-2) + 1] + 1 = C(n-2) + 2 = ... \\
&= C(n-i) + i = ... = C(0) + n = 1 + n.
\end{aligned}$$

3. a. Let $M(n)$ be the number of multiplications made by the algorithm. We have the following recurrence relation for it:

$$M(n) = M(n-1) + 2, \quad M(1) = 0.$$

We can solve it by backward substitutions:

$$\begin{aligned}
M(n) &= M(n-1)+2 \\
&= [M(n-2)+2]+2 = M(n-2)+2+2 \\
&= [M(n-3)+2]+2+2 = M(n-3)+2+2+2 \\
&= ... \\
&= M(n-i)+2i \\
&= ... \\
&= M(1)+2(n-1) = 2(n-1).
\end{aligned}$$

b. Here is a pseudocode for the nonrecursive option:

Algorithm *NonrecS*(n)
//Computes the sum of the first n cubes nonrecursively
//Input: A positive integer n
//Output: The sum of the first n cubes.
$S \leftarrow 1$
for $i \leftarrow 2$ **to** n **do**
    $S \leftarrow S + i * i * i$
return S

The number of multiplications made by this algorithm will be

$$\sum_{i=2}^{n} 2 = 2\sum_{i=2}^{n} 1 = 2(n-1).$$

This is exactly the same number as in the recursive version, but the nonrecursive version doesn't carry the time and space overhead associated with the recursion's stack.

4. a. $Q(n) = Q(n-1) + 2n - 1 \quad \text{for } n > 1, \quad Q(1) = 1.$

Computing the first few terms of the sequence yields the following:
$Q(2) = Q(1) + 2 \cdot 2 - 1 = 1 + 2 \cdot 2 - 1 = 4;$
$Q(3) = Q(2) + 2 \cdot 3 - 1 = 4 + 2 \cdot 3 - 1 = 9;$
$Q(4) = Q(3) + 2 \cdot 4 - 1 = 9 + 2 \cdot 4 - 1 = 16.$

Thus, it appears that $Q(n) = n^2$. We'll check this hypothesis by substituting this formula into the recurrence equation and the initial condition. The left hand side yields $Q(n) = n^2$. The right hand side yields

$$Q(n-1) + 2n - 1 = (n-1)^2 + 2n - 1 = n^2.$$

The initial condition is verified immediately: $Q(1) = 1^2 = 1$.

b. $M(n) = M(n-1) + 1$ for $n > 1$, $M(1) = 0$. Solving it by backward substitutions (it's almost identical to the factorial example—see Example 1 in the section) or by applying the formula for the nth term of an arithmetical progression yields $M(n) = n - 1$.

c. Let $C(n)$ be the number of additions and subtractions made by the algorithm. The recurrence for $C(n)$ is $C(n) = C(n-1) + 3$ for $n > 1$, $C(1) = 0$. Solving it by backward substitutions or by applying the formula for the nth term of an arithmetical progression yields $C(n) = 3(n-1)$.

Note: If we don't include in the count the subtractions needed to decrease n, the recurrence will be $C(n) = C(n-1) + 2$ for $n > 1$, $C(1) = 0$. Its solution is $C(n) = 2(n-1)$.

5. a. The number of moves is given by the formula: $M(n) = 2^n - 1$. Hence

$$\frac{2^{64} - 1}{60 \cdot 24 \cdot 365} \approx 3.5 \cdot 10^{13} \text{ years}$$

vs. the age of the Universe estimated to be about $13 \cdot 10^9$ years.

b. Observe that for every move of the ith disk, the algorithm first moves the tower of all the disks smaller than it to another peg (this requires one move of the $(i+1)$st disk) and then, after the move of the ith disk, this smaller tower is moved on the top of it (this again requires one move of the $(i+1)$st disk). Thus, for each move of the ith disk, the algorithm moves the $(i+1)$st disk exactly twice. Since for $i = 1$, the number of moves is equal to 1, we have the following recurrence for the number of moves made by the ith disk:

$$m(i+1) = 2m(i) \quad \text{for } 1 \le i < n, \quad m(1) = 1.$$

Its solution is $m(i) = 2^{i-1}$ for $i = 1, 2, ..., n$. (The easiest way to obtain this formula is to use the formula for the generic term of a geometric progression.) Note that the answer agrees nicely with the formula for the total number of moves:

$$M(n) = \sum_{i=1}^{n} m(i) = \sum_{i=1}^{n} 2^{i-1} = 1 + 2 + \cdots + 2^{n-1} = 2^n - 1.$$

6. If $n = 1$, move the single disk from peg A first to peg B and then from peg B to peg C. If $n > 1$, do the following:
transfer recursively the top $n - 1$ disks from peg A to peg C through peg B

move the disk from peg A to peg B
transfer recursively $n-1$ disks from peg C to peg A through peg B
move the disk from peg B to peg C
transfer recursively $n-1$ disks from peg A to peg C through peg B.

The recurrence relation for the number of moves $M(n)$ is

$$M(n) = 3M(n-1) + 2 \quad \text{for } n > 1, \quad M(1) = 2.$$

It can be solved by backward substitutions as follows

$$\begin{aligned}
M(n) &= 3M(n-1) + 2 \\
&= 3[3M(n-2) + 2] + 2 = 3^2 M(n-2) + 3 \cdot 2 + 2 \\
&= 3^2[3M(n-3) + 2] + 3 \cdot 2 + 2 = 3^3 M(n-3) + 3^2 \cdot 2 + 3 \cdot 2 + 2 \\
&= \ldots \\
&= 3^i M(n-i) + 2(3^{i-1} + 3^{i-2} + \cdots + 1) = 3^i M(n-i) + 3^i - 1 \\
&= \ldots \\
&= 3^{n-1} M(1) + 3^{n-1} - 1 = 3^{n-1} \cdot 2 + 3^{n-1} - 1 = 3^n - 1.
\end{aligned}$$

7. a. We'll verify by substitution that $A(n) = \lfloor \log_2 n \rfloor$ satisfies the recurrence for the number of additions

$$A(n) = A(\lfloor n/2 \rfloor) + 1 \quad \text{for every } n > 1.$$

Let n be even, i.e., $n = 2k$.
The left-hand side is:
$A(n) = \lfloor \log_2 n \rfloor = \lfloor \log_2 2k \rfloor = \lfloor \log_2 2 + \log_2 k \rfloor = (1 + \lfloor \log_2 k \rfloor) = \lfloor \log_2 k \rfloor + 1$.
The right-hand side is:
$A(\lfloor n/2 \rfloor) + 1 = A(\lfloor 2k/2 \rfloor) + 1 = A(k) + 1 = \lfloor \log_2 k \rfloor + 1$.

Let n be odd, i.e., $n = 2k + 1$.
The left-hand side is:
$A(n) = \lfloor \log_2 n \rfloor = \lfloor \log_2 (2k+1) \rfloor =$ using $\lfloor \log_2 x \rfloor = \lceil \log_2 (x+1) \rceil - 1$
$\lceil \log_2 (2k+2) \rceil - 1 = \lceil \log_2 2(k+1) \rceil - 1$
$= \lceil \log_2 2 + \log_2 (k+1) \rceil - 1 = 1 + \lceil \log_2 (k+1) \rceil - 1 = \lfloor \log_2 k \rfloor + 1$.
The right-hand side is:
$A(\lfloor n/2 \rfloor) + 1 = A(\lfloor (2k+1)/2 \rfloor) + 1 = A(\lfloor k + 1/2 \rfloor) + 1 = A(k) + 1 = \lfloor \log_2 k \rfloor + 1$.

The initial condition is verified immediately: $A(1) = \lfloor \log_2 1 \rfloor = 0$.

b. The recurrence relation for the number of additions is identical to the one for the recursive version:

$$A(n) = A(\lfloor n/2 \rfloor) + 1 \quad \text{for } n > 1, \quad A(1) = 0,$$

with the solution $A(n) = \lfloor \log_2 n \rfloor + 1$.

8. a. **Algorithm** *Power*(n)
//Computes 2^n recursively by the formula $2^n = 2^{n-1} + 2^{n-1}$
//Input: A nonnegative integer n
//Output: Returns 2^n
if $n = 0$ **return** 1
else return $Power(n-1) + Power(n-1)$

b. $A(n) = 2A(n-1) + 1, \;\; A(0) = 0.$

$$\begin{aligned}
A(n) &= 2A(n-1) + 1 \\
&= 2[2A(n-2) + 1] + 1 = 2^2 A(n-2) + 2 + 1 \\
&= 2^2[2A(n-3) + 1] + 2 + 1 = 2^3 A(n-3) + 2^2 + 2 + 1 \\
&= \ldots \\
&= 2^i A(n-i) + 2^{i-1} + 2^{i-2} + \cdots + 1 \\
&= \ldots \\
&= 2^n A(0) + 2^{n-1} + 2^{n-2} + \cdots + 1 = 2^{n-1} + 2^{n-2} + \cdots + 1 = 2^n - 1.
\end{aligned}$$

c.

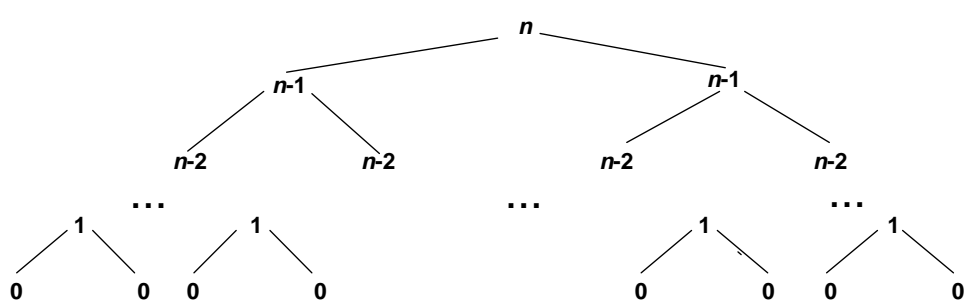

The tree of recursive calls for this algorithm looks as follows:

Note that it has one extra level compared to the similar tree for the Tower of Hanoi puzzle.

d. It's a very bad algorithm because it is vastly inferior to the algorithm that simply multiplies an accumulator by 2 n times, not to mention much more efficient algorithms discussed later in the book. Even if only additions are allowed, adding two 2^{n-1} times is better than this algorithm.

9. a. The algorithm computes the value of the smallest element in a given array.

   b. The recurrence for the number of key comparisons is

$$C(n) = C(n-1) + 1 \quad \text{for } n > 1, \quad C(1) = 0.$$

   Solving it by backward substitutions yields $C(n) = n - 1$.

10. Let $C_w(n)$ be the number of times the adjacency matrix element is checked in the worst case (the graph is complete). We have the following recurrence for $C_w(n)$

$$C_w(n) = C_w(n-1) + n - 1 \quad \text{for } n > 1, \quad C(1) = 0.$$

   Solving the recurrence by backward substitutions yields the following:

$$\begin{aligned}
C_w(n) &= C_w(n-1) + n - 1 \\
&= [C_w(n-2) + n - 2] + n - 1 \\
&= [C_w(n-3) + n - 3] + n - 2 + n - 1 \\
&= \ldots \\
&= C_w(n-i) + (n-i) + (n-i+1) + \cdots + (n-1) \\
&= \ldots \\
&= C_w(1) + 1 + 2 + \cdots + (n-1) = 0 + (n-1)n/2 = (n-1)n/2.
\end{aligned}$$

   This result could also be obtained directly by observing that in the worst case the algorithm checks every element below the main diagonal of the adjacency matrix of a given graph.

11. a. Let $M(n)$ be the number of multiplications made by the algorithm based on the formula $\det A = \sum_{j=0}^{n-1} s_j a_{0j} \det A_j$. If we don't include multiplications by s_j, which are just ± 1, then

$$M(n) = \sum_{j=0}^{n-1} (M(n-1) + 1),$$

   i.e.,

$$M(n) = n(M(n-1) + 1) \quad \text{for } n > 1 \quad \text{and} \quad M(1) = 0.$$

   b. Since $M(n) = nM(n-1) + n$, the sequence $M(n)$ grows to infinity at least as fast as the factorial function defined by $F(n) = nF(n-1)$.

12. The number of squares added on the nth iteration to each of the four symmertic sides of the von Neumann neighborhood is equal to n. Hence we obtain the following recurrence for $S(n)$, the total number of squares in the neighborhood after the nth iteration:

$$S(n) = S(n-1) + 4n \quad \text{for } n > 0 \quad \text{and} \quad S(0) = 1.$$

Solving the recurrence by backward substitutions yields the following:

$$\begin{aligned}
S(n) &= S(n-1) + 4n \\
&= [S(n-2) + 4(n-1)] + 4n = S(n-2) + 4(n-1) + 4n \\
&= [S(n-3) + 4(n-2)] + 4(n-1) + 4n = S(n-3) + 4(n-2) + 4(n-1) + 4n \\
&= ... \\
&= S(n-i) + 4(n-i+1) + 4(n-i+2) + \cdots + 4n \\
&= ... \\
&= S(0) + 4 \cdot 1 + 4 \cdot 2 + \cdots + 4n = 1 + 4(1 + 2 + \cdots + n) \\
&= 1 + 4n(n+1)/2 = 2n^2 + 2n + 1.
\end{aligned}$$

13. a. Let $T(n)$ be the number of minutes needed to fry n hamburgers by the algorithm given. Then we have the following recurrence for $T(n)$:

$$T(n) = T(n-2) + 2 \ \text{ for } n > 2, \quad T(1) = 2, \ \ T(2) = 2.$$

Its solution is $T(n) = n$ for every even $n > 0$ and $T(n) = n + 1$ for every odd $n > 0$ can be obtained either by backward substitutitons or by applying the formula for the generic term of an arithmetical progression.

b. The algorithm fails to execute the task of frying n hamburgers in the minimum amount of time for any odd $n > 1$. In particular, it requires $T(3) = 4$ minutes to fry three hamburgers, whereas one can do this in 3 minutes: First, fry pancakes 1 and 2 on one side. Then fry pancake 1 on the second side together with pancake 3 on its first side. Finally, fry both pancakes 2 and 3 on the second side.

c. If $n \leq 2$, fry the hamburger (or the two hamburgers together if $n = 2$) on each side. If $n = 3$, fry the pancakes in 3 minutes as indicated in the answer to the part b question. If $n > 3$, fry two hamburgers together on each side and then fry the remaining $n - 2$ hamburgers by the same algorithm. The recurrence for the number of minutes needed to fry n hamburgers looks now as follows:

$$T(n) = T(n-2) + 2 \ \text{ for } n > 3, \quad T(1) = 2, \ \ T(2) = 2, \ \ T(3) = 3.$$

For every $n > 1$, this algorithm requires n minutes to do the job. This is the minimum time possible because n pancakes have $2n$ sides to be fried

and any algorithm can fry no more than two sides in one minute. The algorithm is also obviously optimal for the trivial case of $n = 1$, requiring two minutes to fry a single hamburger on both sides.

Note: The case of $n = 3$ is a well-known puzzle, which dates back at least to 1943. Its algorithmic version for an arbitrary n is included in *Algorithmic Puzzles* by A. Levitin and M. Levitin, Oxford University Press, 2011, Problem 16.

14. The problem can be solved by a recursive algorithm. Indeed, by asking just one question, we can eliminate the number of people who can be a celebrity by 1, solve the problem for the remaining group of $n - 1$ people recursively, and then verify the returned solution by asking no more than two questions. Here is a more detailed description of this algorithm:

    If $n = 1$, return that one person as a celebrity. If $n > 1$, proceed as follows:

Step 1 Select two people from the group given, say, A and B, and ask A whether A knows B. If A knows B, remove A from the remaining people who can be a celebrity; if A doesn't know B, remove B from this group.

Step 2 Solve the problem recursively for the remaining group of $n - 1$ people who can be a celebrity.

Step 3 If the solution returned in Step 2 indicates that there is no celebrity among the group of $n - 1$ people, the larger group of n people cannot contain a celebrity either. If Step 2 identified as a celebrity a person other than either A or B, say, C, ask whether C knows the person removed in Step 1 and, if the answer is no, whether the person removed in Step 1 knows C. If the answer to the second question is yes," return C as a celebrity and "no celebrity" otherwise. If Step 2 identified B as a celebrity, just ask whether B knows A: return B as a celebrity if the answer is no and "no celebrity" otherwise. If Step 2 identified A as a celebrity, ask whether B knows A: return A as a celebrity if the answer is yes and "no celebrity" otherwise.

The recurrence for $Q(n)$, the number of questions needed in the worst case, is as follows:

$$Q(n) = Q(n-1) + 3 \quad \text{for } n > 2, \quad Q(2) = 2, \quad Q(1) = 0.$$

Its solution is $Q(n) = 2 + 3(n-2)$ for $n > 1$ and $Q(1) = 0$.

Note: A discussion of this problem, including an implementation of this algorithm in a Pascal-like pseudocode, can be found in Udi Manber's *Introduction to Algorithms: A Creative Approach.* Addison-Wesley, 1989.

Exercises 2.5

1. Find a Web site dedicated to applications of the Fibonacci numbers and study it.

2. *Fibonacci's rabbits problem* A man put a pair of rabbits in a place surrounded by a wall. How many pairs of rabbits will be there in a year if the initial pair of rabbits (male and female) are newborn, and all rabbit pairs are not fertile during their first month of life but thereafter give birth to one new male/female pair at the end of every month?

3. *Climbing stairs* Find the number of different ways to climb an n-stair staircase if each step is either or two stairs. For example, a 3-stair staircase can be climbed three ways: 1-1-1, 1-2, and 2-1.

4. How many even numbers are there among the first n Fibonacci numbers? Give a closed-form formula valid for every $n > 0$.

5. Check by direct substitutions that the function $\frac{1}{\sqrt{5}}(\phi^n - \hat{\phi}^n)$ indeed satisfies recurrence (2.6) and initial conditions (2.7).

6. The maximum values of the Java primitive types `int` and `long` are $2^{31} - 1$ and $2^{63} - 1$, respectively. Find the smallest n for which the nth Fibonacci number is not going to fit in a memory allocated for
   a. the type `int`. b. the type `long`.

7. Consider the recursive definition-based algorithm for computing the nth Fibonacci number $F(n)$. Let $C(n)$ and $Z(n)$ be the number of times $F(1)$ and $F(0)$, respectively, are computed. Prove that
   a. $C(n) = F(n)$. b. $Z(n) = F(n-1)$.

8. Improve algorithm *Fib* of the text so that it requires only $\Theta(1)$ space.

9. Prove the equality

$$\begin{bmatrix} F(n-1) & F(n) \\ F(n) & F(n+1) \end{bmatrix} = \begin{bmatrix} 0 & 1 \\ 1 & 1 \end{bmatrix}^n \quad \text{for } n \geq 1.$$

10. $\triangleright$ How many modulo divisions are made by Euclid's algorithm on two consecutive Fibonacci numbers $F(n)$ and $F(n-1)$ as the algorithm's input?

11. *Dissecting a Fibonacci rectangle* Given a rectangle whose sides are two consecutive Fibonacci numbers, design an algorithm to dissect it into squares with no more than two of the squares be of the same size. What is the time efficiency class of your algorithm?

12. In the language of your choice, implement two algorithms for computing the last five digits of the nth Fibonacci number that are based on (a) the recursive definition-based algorithm $F(n)$; (b) the iterative definition-based algorithm $Fib(n)$. Perform an experiment to find the largest value of n for which your programs run under 1 minute on your computer.

Hints to Exercises 2.5

1. Use a search engine.
2. Set up an equation expressing the number of rabbits after n months in terms of the number of rabbits in some previous months.
3. There are several ways to solve this problem. The most elegant of them makes it possible to put the problem in this section.
4. Writing down the first, say, ten Fibonacci numbers makes the pattern obvious.
5. It is easier to substitute ϕ^n and $\hat{\phi}^n$ into the recurrence equation separately. Why will this suffice?
6. Use an approximate formula for $F(n)$ to find the smallest values of n to exceed the numbers given.
7. Set up the recurrence relations for $C(n)$ and $Z(n)$, with appropriate initial conditions, of course.
8. All the information needed on each iteration of the algorithm is the values of the last two consecutive Fibonacci numbers. Modify the algorithm to take advantage of this fact.
9. Prove it by mathematical induction.
10. Consider first a small example such as computing $\gcd(13, 8)$.
11. Take advantage of the special nature of the rectangle's dimensions.
12. The last k digits of an integer N can be obtained by computing $N \bmod 10^k$. Performing all operations of your algorithms modulo 10^k (see Appendix A) will enable you to circumvent the exponential growth of the Fibonacci numbers. Also note that Section 2.6 is devoted to a general discussion of the empirical analysis of algorithms.

Solutions to Exercises 2.5

1. n/a

2. Let $R(n)$ be the number of rabbit pairs at the end of month n. Clearly, $R(0) = 1$ and $R(1) = 1$. For every $n > 1$, the number of rabbit pairs, $R(n)$, is equal to the number of pairs at the end of month $n-1$, $R(n-1)$, plus the number of rabbit pairs born at the end of month n, which is according to the problem's assumptions is equal to $R(n-2)$, the number of rabbit pairs at the end of month $n-2$. Thus, we have the recurrence relation

$$R(n) = R(n-1) + R(n-2) \text{ for } n > 1, \quad R(0) = 1, \; R(1) = 1.$$

The following table gives the values of the first thirteen terms of the sequence, called the *Fibonacci numbers*, defined by this recurrence relation:

n	0	1	2	3	4	5	6	7	8	9	10	11	12
$R(n)$	1	1	2	3	5	8	13	21	34	55	89	144	233

Note that $R(n)$ differs slightly from the canonical Fibonacci sequence, which is defined by the same recurrence equation $F(n) = F(n-1) + F(n-2)$ but the different initial conditions, namely, $F(0) = 0$ and $F(1) = 1$. Obviously, $R(n) = F(n+1)$ for $n \geq 0$.

Note: The problem was included by Leonardo of Pisa (aka Fibonacci) in his 1202 book *Liber Abaci*, in which he advocated usage of the Hindu-Arabic numerals.

3. Let $W(n)$ be the number of different ways to climb an n-stair staircase. $W(n-1)$ of them start with a one-stair climb and $W(n-2)$ of them start with a two-stair climb. Thus,

$$W(n) = W(n-1) + W(n-2) \quad \text{for } n \geq 3, \quad W(1) = 1, \quad W(2) = 2.$$

Solving this recurrence either "from scratch" or better yet noticing that the solution runs one step ahead of the canonical Fibonacci sequence $F(n)$, we obtain $W(n) = F(n+1)$ for $n \geq 1$.

4. Starting with $F(0) = 0$ and $F(1) = 1$ and the rule $F(n) = F(n-1) + F(n-2)$ for every subsequent element of the sequence, it's easy to see that the Fibonacci numbers form the following pattern

even, odd, odd, even, odd, odd, ...

Hence the number of even numbers among the first n Fibonacci numbers can be obtained by the formula $\lceil n/3 \rceil$.

5. On substituting ϕ^n into the left-hand side of the equation, we obtain $F(n) - F(n-1) - F(n-2) = \phi^n - \phi^{n-1} - \phi^{n-2} = \phi^{n-2}(\phi^2 - \phi - 1) = 0$ because ϕ is one of the roots of the characteristic equation $r^2 - r - 1 = 0$. The verification of $\hat{\phi}^n$ works out for the same reason. Since the equation $F(n) - F(n-1) - F(n-2) = 0$ is homogeneous and linear, any linear combination of its solutions ϕ^n and $\hat{\phi}^n$, i.e., any sequence of the form $\alpha\phi^n + \beta\hat{\phi}^n$ will also be a solution to $F(n) - F(n-1) - F(n-2) = 0$. In particular, it will be the case for the Fibonacci sequence $\frac{1}{\sqrt{5}}\phi^n - \frac{1}{\sqrt{5}}\hat{\phi}^n$. Both initial conditions are checked out in a quite straightforward manner (but, of course, not individually for ϕ^n and $\hat{\phi}^n$).

6. a. The question is to find the smallest value of n such that $F(n) > 2^{31} - 1$. Using the formula $F(n) = \frac{1}{\sqrt{5}}\phi^n$ rounded to the nearest integer, we get (approximately) the following inequality:

$$\frac{1}{\sqrt{5}}\phi^n > 2^{31} - 1 \quad \text{or} \quad \phi^n > \sqrt{5}(2^{31} - 1).$$

After taking natural logarithms of both hand sides, we obtain

$$n > \frac{\ln(\sqrt{5}(2^{31} - 1))}{\ln \phi} \approx 46.3.$$

Thus, the answer is $n = 47$.

b. Similarly, we have to find the smallest value of n such that $F(n) > 2^{63} - 1$. Thus,

$$\frac{1}{\sqrt{5}}\phi^n > 2^{63} - 1, \quad \text{or} \quad \phi^n > \sqrt{5}(2^{63} - 1)$$

or, after taking natural logarithms of both hand sides,

$$n > \frac{\ln(\sqrt{5}(2^{63} - 1))}{\ln \phi} \approx 92.4.$$

Thus, the answer is $n = 93$.

7. Since $F(n)$ is computed recursively by the formula $F(n) = F(n-1) + F(n-2)$, the recurrence equations for $C(n)$ and $Z(n)$ will be the same as the recurrence for $F(n)$. The initial conditions will be:

$$C(0) = 0, \quad C(1) = 1 \quad \text{and} \quad Z(0) = 1, \quad Z(1) = 0$$

for $C(n)$ and $Z(n)$, respectively. Therefore, since both the recurrence equation and the initial conditions for $C(n)$ and $F(n)$ are the same, $C(n) =$

$F(n)$. As to the assertion that $Z(n) = F(n-1)$, it is easy to see that it should be the case since the sequence $Z(n)$ looks as follows:

$$1,\ 0,\ 1,\ 1,\ 2,\ 3,\ 5,\ 8,\ 13,\ 21,\ \ldots,$$

i.e., it is the same as the Fibonacci numbers shifted one position to the right. This can be formally proved by checking that the sequence $F(n-1)$ (in which $F(-1)$ is defined as 1) satisfies the recurrence relation

$$Z(n) = Z(n-1) + Z(n-2) \quad \text{for } n > 1 \quad \text{and} \quad Z(0) = 1, \quad Z(1) = 0.$$

It can also be proved either by mathematical induction or by deriving an explicit formula for $Z(n)$ and showing that this formula is the same as the value of the explicit formula for $F(n)$ with n replaced by $n-1$.

8. **Algorithm** *Fib2(n)*
//Computes the n-th Fibonacci number using just two variables
//Input: A nonnegative integer n
//Output: The n-th Fibonacci number
$u \leftarrow 0; \quad v \leftarrow 1$
for $i \leftarrow 2$ **to** n **do**
    $v \leftarrow v + u$
    $u \leftarrow v - u$
if $n = 0$ **return** 0
else return v

9. (i) The validity of the equality for $n = 1$ follows immediately from the definition of the Fibonacci sequence.
(ii) Assume that

$$\begin{bmatrix} F(n-1) & F(n) \\ F(n) & F(n+1) \end{bmatrix} = \begin{bmatrix} 0 & 1 \\ 1 & 1 \end{bmatrix}^n \quad \text{for a positive integer } n.$$

We need to show that then

$$\begin{bmatrix} F(n) & F(n+1) \\ F(n+1) & F(n+2) \end{bmatrix} = \begin{bmatrix} 0 & 1 \\ 1 & 1 \end{bmatrix}^{n+1}.$$

Indeed,

$$\begin{aligned} \begin{bmatrix} 0 & 1 \\ 1 & 1 \end{bmatrix}^{n+1} &= \begin{bmatrix} 0 & 1 \\ 1 & 1 \end{bmatrix} \begin{bmatrix} 0 & 1 \\ 1 & 1 \end{bmatrix}^n \\ &= \begin{bmatrix} 0 & 1 \\ 1 & 1 \end{bmatrix} \begin{bmatrix} F(n-1) & F(n) \\ F(n) & F(n+1) \end{bmatrix} = \begin{bmatrix} F(n) & F(n+1) \\ F(n+1) & F(n+2) \end{bmatrix}. \end{aligned}$$

10. The principal observation here is the fact that Euclid's algorithm replaces two consecutive Fibonacci numbers as its input by another pair of consecutive Fibonacci numbers, namely:

$$\gcd(F(n), F(n-1)) = \gcd(F(n-1), F(n-2)) \quad \text{for every } n \geq 4.$$

Indeed, since $F(n-2) < F(n-1)$ for every $n \geq 4$,

$$F(n) = F(n-1) + F(n-2) < 2F(n-1).$$

Therefore for every $n \geq 4$, the quotient and remainder of division of $F(n)$ by $F(n-1)$ are 1 and $F(n) - F(n-1) = F(n-2)$, respectively. This is exactly what we asserted at the beginning of the solution. In turn, this leads to the following recurrence for the number of of divisions $D(n)$:

$$D(n) = D(n-1) + 1 \quad \text{for } n \geq 4, \quad D(3) = 1,$$

whose initial condition $D(3) = 1$ is obtained by tracing the algorithm on the input pair $F(3), F(2)$, i.e., 2,1. The solution to this recurrence is:

$$D(n) = n - 2 \quad \text{for every } n \geq 3.$$

(One can also easily find directly that $D(2) = 1$ and $D(1) = 0$.)

11.

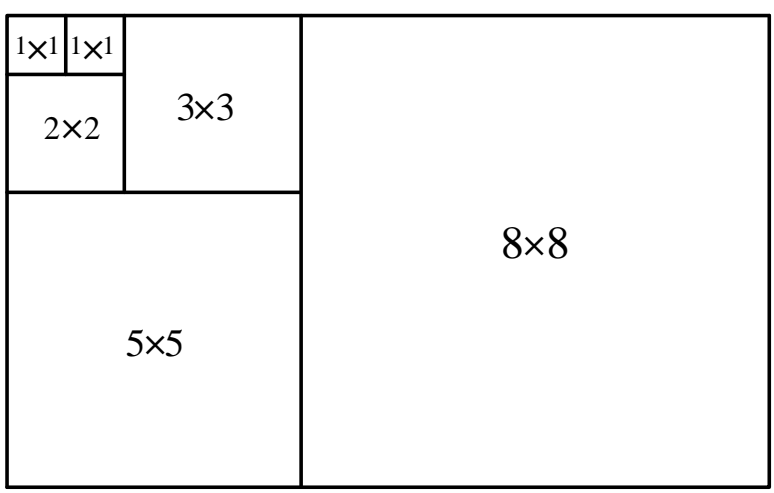

Given a rectangle with sides $F(n)$ and $F(n+1)$, the problem can be solved by the following recursive algorithm. If $n = 1$, the problem is already solved because the rectangle is a 1×1 square. If $n > 1$, dissect the rectangle into the $F(n) \times F(n)$ square and the rectangle with sides $F(n-1)$ and $F(n)$ and then dissect the latter by the same algorithm. The algorithm is illustrated below for the 8×13 square.

Since the algorithm dissects the rectangle with sides $F(n)$ and $F(n+1)$ into n squares—which can be formally obtained by solving the recurrence for the number of squares $S(n) = S(n-1)+1$, $S(1) = 1$—its time efficiency falls into the $\Theta(n)$ class.

12. n/a

Exercises 2.6

1. Consider the following well-known sorting algorithm (we shall study it more closely later in the book) with a counter inserted to count the number of key comparisons.

   Algorithm *SortAnalysis*$(A[0..n-1])$
   //Input: An array $A[0..n-1]$ of n orderable elements
   //Output: The total number of key comparisons made
   $count \leftarrow 0$
   for $i \leftarrow 1$ **to** $n-1$ **do**
   $\quad v \leftarrow A[i]$
   $\quad j \leftarrow i-1$
   $\quad$ **while** $j \geq 0$ **and** $A[j] > v$ **do**
   $\quad\quad count \leftarrow count + 1$
   $\quad\quad A[j+1] \leftarrow A[j]$
   $\quad\quad j \leftarrow j-1$
   $\quad A[j+1] \leftarrow v$

   Is the comparison counter inserted in the right place? If you believe it is, prove it; if you believe it is not, make an appropriate correction.

2. a. Run the program of Problem 1, with a properly inserted counter (or counters) for the number of key comparisons, on 20 random arrays of sizes 1000, 1500, 2000, 2500,...,9000, 9500.

   b. Analyze the data obtained to form a hypothesis about the algorithm's average-case efficiency.

   c. Estimate the number of key comparisons one should expect for a randomly generated array of size 10,000 sorted by the same algorithm.

3. Repeat Problem 2 by measuring the program's running time in milliseconds.

4. Hypothesize a likely efficiency class of an algorithm based on the following empirical observations of its basic operation's count:

size	1000	2000	3000	4000	5000	6000	7000	8000	9000	10000
count	11,966	24,303	39,992	53,010	67,272	78,692	91,274	113,063	129,799	140,538

5. What scale transformation will make a logarithmic scatterplot look like a linear one?

6. How can we distinguish a scatterplot for an algorithm in $\Theta(\lg \lg n)$ from a scatterplot for an algorithm in $\Theta(\lg n)$?

7. a. Find empirically the largest number of divisions made by Euclid's algorithm for computing $\gcd(m, n)$ for $1 \leq n \leq m \leq 100$.

   b. For each positive integer k, find empirically the smallest pair of integers $1 \leq n \leq m \leq 100$ for which Euclid's algorithm needs to make k divisions in order to find $\gcd(m, n)$.

8. The average-case efficiency of Euclid's algorithm on inputs of size n can be measured by the average number of divisions $D_{avg}(n)$ made by the algorithm in computing $\gcd(n, 1)$, $\gcd(n, 2)$, ..., $\gcd(n, n)$. For example,

$$D_{avg}(5) = \frac{1}{5}(1 + 2 + 3 + 2 + 1) = 1.8.$$

   Produce a scatterplot of $D_{avg}(n)$ and indicate a likely average-case efficiency class of the algorithm.

9. Run an experiment to ascertain the efficiency class of the sieve of Eratosthenes (see Section 1.1).

10. Run a timing experiment for the three algorithms for computing $\gcd(m, n)$ presented in Section 1.1.

Hints to Exercises 2.6

1. Does it return a correct comparison count for every array of size 2?
2. Debug your comparison counting and random input generating for small array sizes first.
3. On a reasonably fast desktop, you may well get zero time, at least for smaller sizes in your sample. Section 2.6 mentions a trick for overcoming this difficulty.
4. Check how fast the count values grow with doubling the size.
5. A similar question was discussed in the section.
6. Compare the values of the functions $\lg \lg n$ and $\lg n$ for $n = 2^k$.
7. Insert the division counter into a program implementing the algorithm and run it for the input pairs in the range indicated.
8. Get the empirical data for random values of n in a range of between, say, 10^2 and 10^4 or 10^5 and plot the data obtained. (You may want to use different scales for the axes of your coordinate system.)
9. n/a
10. n/a

Solutions to Exercises 2.6

1. It doesn't count the comparison $A[j] > v$ when the comparison fails (and, hence, the body of the while loop is not executed). If the language implies that the second comparison will always be executed even if the first clause of the conjunction fails, the count should be simply incremented by one either right before the **while** statement or right after the **while** statement's end. If the second clause of the conjunction is not executed after the first clause fails, we should add the line

   $$\textbf{if } j \geq 0 \;\; count \leftarrow count + 1$$

   right after the **while** statement's end.

2. a. One should expect numbers very close to $n^2/4$ (the approximate theoretical number of key comparisons made by insertion sort on random arrays).

   b. The closeness of the ratios $C(n)/n^2$ to a constant suggests the $\Theta(n^2)$ average-case efficiency. The same conclusion can also be drawn by observing the four-fold increase in the number of key comparisons in response to doubling the array's size.

   c. $C(10,000)$ can be estimated either as $10,000^2/4$ or as $4C(5,000)$.

3. See the answers to Exercise 2. Note, however, that the timing data is inherently much less accurate and volatile than the counting data.

4. The data exhibits a behavior indicative of an $n \lg n$ algorithm.

5. If $M(n) \approx c \log n$, then the transformation $n = a^k$ $(a > 1)$ will yield $M(a^k) \approx (c \log a)k$.

6. The function $\lg \lg n$ grows much more slowly than the slow-growing function $\lg n$. Also, if we transform the plots by substitution $n = 2^k$, the plot of the former would look logarithmic while the plot of the latter would appear linear.

7. a. 9 (for $m = 89$ and $n = 55$)

   b. Two consecutive Fibonacci numbers—$m = F_{k+2}$, $n = F_{k+1}$—are the smallest pair of integers $m \geq n > 0$ that requires k comparisons for every $k \geq 2$. (This is a well-known theoretical fact established by G. Lamé (e.g., [KnuII].) For $k = 1$, the answer is F_{k+1} and F_k, which are both equal to 1.

8. The experiment should confirm the known theoretical result: the average-case efficiency of Euclid's algorithm is in $\Theta(\lg n)$. For a slightly different metric $T(n)$ investigated by D. Knuth, $T(n) \approx \frac{12 \ln 2}{\pi^2} \ln n \approx 0.843 \ln n$ (see [KnuII], Section 4.5.3).

9. n/a

10. n/a

This file contains the exercises, hints, and solutions for Chapter 3 of the book "Introduction to the Design and Analysis of Algorithms," 3rd edition, by A. Levitin. The problems that might be challenging for at least some students are marked by $\triangleright$; those that might be difficult for a majority of students are marked by $\blacktriangleright$.

Exercises 3.1

1. a. Give an example of an algorithm that should not be considered an application of the brute-force approach.

   b. Give an example of a problem that cannot be solved by a brute-force algorithm.

2. a. What is the efficiency of the brute-force algorithm for computing a^n as a function of n? As a function of the number of bits in the binary representation of n?

   b. If you are to compute $a^n \bmod m$ where $a > 1$ and n is a large positive integer, how would you circumvent the problem of a very large magnitude of a^n?

3. For each of the algorithms in Problems 4, 5, and 6 of Exercises 2.3, tell whether or not the algorithm is based on the brute-force approach.

4. a. Design a brute-force algorithm for computing the value of a polynomial

   $$p(x) = a_n x^n + a_{n-1} x^{n-1} + \cdots + a_1 x + a_0$$

   at a given point x_0 and determine its worst-case efficiency class.

   b. If the algorithm you designed is in $\Theta(n^2)$, design a linear algorithm for this problem.

   c. Is it possible to design an algorithm with a better-than-linear efficiency for this problem?

5.

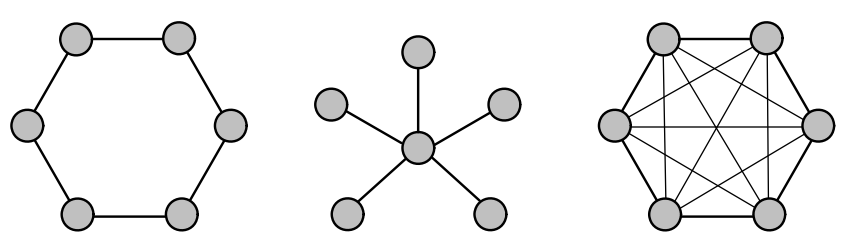

A network topology specifies how computers, printers, and other devices are connected over a network. The figure below illustrates three common topologies of networks: Ring, Star, and Fully Connected Mesh.

Ring Star Fully Connected Mesh

You are given a boolean matrix $A[0..n-1, 0..n-1]$, where $n > 3$, which is supposed to be the adjacency matrix of a graph modeling a network with one of these topologies. Your task is to determine which of these three topologies, if any, the matrix represents. Design a brute-force algorithm for this task and indicate its time efficiency class.

6.

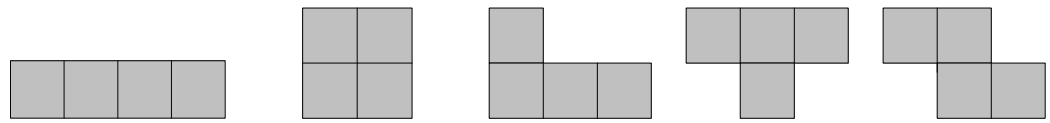

Tetromino tilings Tetrominoes are tiles made of four 1×1 squares There are five types of tetrominoes shown below:

straight tetromino square tetromino L-tetromino T-tetromino Z-tetromino

Is it possible to tile—i.e., cover exactly without overlaps—an 8×8 chessboard with

a. straight tetrominoes? b. square tetrominoes? c. L-tetrominoes?

d. T-tetrominoes? e. Z-tetrominoes?

7. *A stack of fake coins* There are n stacks of n identical-looking coins. All of the coins in one of these stacks are counterfeit, while all the coins in the other stacks are genuine. Every genuine coin weighs 10 grams; every fake weighs 11 grams. You have an analytical scale that can determine the exact weight of any number of coins.

   a. Devise a brute-force algorithm to identify the stack with the fake coins and determine its worst-case efficiency class.

   b. What is the minimum number of weighings needed to identify the stack with the fake coins?

8. Sort the list E, X, A, M, P, L, E in alphabetical order by selection sort.

9. Is selection sort stable? (The definition of a stable sorting algorithm was given in Section 1.3.)

10. Is it possible to implement selection sort for linked lists with the same $\Theta(n^2)$ efficiency as the array version?

11. Sort the list E, X, A, M, P, L, E in alphabetical order by bubble sort.

12. a. Prove that if bubble sort makes no exchanges on its pass through a list, the list is sorted and the algorithm can be stopped.

    b. Write pseudocode of the method that incorporates this improvement.

c. Prove that the worst-case efficiency of the improved version is quadratic.

13. Is bubble sort stable?

14.

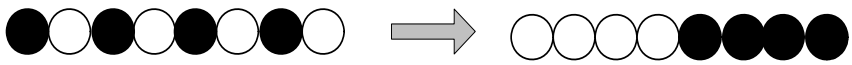

Alternating disks You have a row of $2n$ disks of two colors, n dark and n light. They alternate: dark, light, dark, light, and so on. You want to get all the dark disks to the right-hand end, and all the light disks to the left-hand end. The only moves you are allowed to make are those which interchange the positions of two neighboring disks.

Design an algorithm for solving this puzzle and determine the number of moves it makes. [Gar99]

Hints to Exercises 3.1

1. a. Think of algorithms that have impressed you with their efficiency and/or sophistication. Neither characteristic is indicative of a brute-force algorithm.

   b. Surprisingly, it is not a very easy question to answer. Mathematical problems (including those you have studied in your secondary school and college courses) are a good source of such examples.

2. a. The first question was all but answered in the section. Expressing the answer as a function of the number of bits can be done by using the formula relating the two metrics.

   b. How can we compute $(ab) \bmod m$?

3. It helps to have done the exercises in question.

4. a. The most straightforward algorithm, which is based on substituting x_0 into the formula, is quadratic.

   b. Analyzing what unnecessary computations the quadratic algorithm does should lead you to a better (linear) algorithm.

   c. How many coefficients does a polynomial of degree n have? Can one compute its value at an arbitrary point without processing all of them?

5. For each of the three network topologies, what properties of the matrix should the algorithm check ?

6. The answer to four of the questions is "yes".

7. a. Just apply the brute-force thinking to the problem in question.

   b. The problem can be solved in one weighing.

8. Just trace the algorithm on the input given. (It was done for another input in the section.)

9. Although the majority of elementary sorting algorithms are stable, do not rush with your answer. A general remark about stability made in Section 1.3, where the notion of stability is introduced, could be helpful, too.

10. Generally speaking, implementing an algorithm for a linked list poses problems if the algorithm requires accessing the list's elements not in a sequential order.

11. Just trace the algorithm on the input given. (See an example in the section.)

12. a. A list is sorted if and only if all its adjacent elements are in a correct order. Why?

    b. Add a boolean flag to register the presence or absence of switches.

    c. Identify worst-case inputs first.

13. Can bubble sort change the order of two equal elements in its input?

14. Thinking about the puzzle as a sorting-like problem may or may not lead you to the most simple and efficient solution.

Solutions to Exercises 3.1

1. a. Euclid's algorithm and the standard algorithm for finding the binary representation of an integer are examples from the algorithms previously mentioned in this book. There are, of course, many more examples in its other chapters.

   b. Solving nonlinear equations or computing definite integrals are examples of problems that cannot be solved exactly (except for special instances) by any algorithm.

2. a. $M(n) = n \approx 2^b$ where $M(n)$ is the number of multiplications made by the brute-force algorithm in computing a^n and b is the number of bits in the n's binary representation. Hence, the efficiency is linear as a function of n and exponential as a function of b.

   b. Perform all the multiplications modulo m, i.e.,

$$a^i \bmod m = (a^{i-1} \bmod m \cdot a \bmod m) \bmod m \quad \text{for } i = 1, ..., n.$$

3. Problem 4 (computes $\sum_1^n i^2$): yes

   Problem 5 (computes the range of an array's values): yes

   Problem 6 (checks whether a matrix is symmetric): yes

4. a. Here is a pseudocode of the most straightforward version:

```
Algorithm BruteForcePolynomialEvaluation(P[0..n], x)
//The algorithm computes the value of polynomial P at a given point x
//by the "highest-to-lowest term" brute-force algorithm
//Input: Array P[0..n] of the coefficients of a polynomial of degree n,
//       stored from the lowest to the highest and a number x
//Output: The value of the polynomial at the point x
p ← 0.0
for i ← n downto 0 do
    power ← 1
    for j ← 1 to i do
        power ← power * x
    p ← p + P[i] * power
return p
```

   We will measure the input's size by the polynomial's degree n. The basic operation of this algorithm is a multiplication of two numbers; the number of multiplications $M(n)$ depends on the polynomial's degree only.

Although it is not difficult to find the total number of multiplications in this algorithm, we can count just the number of multiplications in the algorithm's inner-most loop to find the algorithm's efficiency class:

$$M(n) = \sum_{i=0}^{n} \sum_{j=1}^{i} 1 = \sum_{i=0}^{n} i == \frac{n(n+1)}{2} \in \Theta(n^2).$$

b. The above algorithm is very inefficient: we recompute powers of x again and again as if there were no relationship among them. Thus, the obvious improvement is based on computing consecutive powers more efficiently. If we proceed from the highest term to the lowest, we could compute x^{i-1} by using x^i but this would require a division and hence a special treatment for $x = 0$. Alternatively, we can move from the lowest term to the highest and compute x^i by using x^{i-1}. Since the second alternative uses multiplications instead of divisions and does not require any special treatment for $x = 0$, it is both more efficient and cleaner. It leads to the following algorithm:

Algorithm *BetterBruteForcePolynomialEvaluation*($P[0..n]$, x)
//The algorithm computes the value of polynomial P at a given point x
//by the "lowest-to-highest term" algorithm
//Input: Array $P[0..n]$ of the coefficients of a polynomial of degree n,
// from the lowest to the highest, and a number x
//Output: The value of the polynomial at the point x
$p \leftarrow P[0]$; $power \leftarrow 1$
for $i \leftarrow 1$ **to** n **do**
  $power \leftarrow power * x$
  $p \leftarrow p + P[i] * power$
return p

The number of multiplications here is

$$M(n) = \sum_{i=1}^{n} 2 = 2n$$

(while the number of additions is n), i.e., we have a linear algorithm.

Note: Horner's Rule discussed in Section 6.5 needs only n multiplications (and n additions) to solve this problem.

c. No, because any algorithm for evaluating an arbitrary polynomial of degree n at an arbitrary point x must process all its $n + 1$ coefficients. (Note that even when $x = 1$, $p(x) = a_n + a_{n-1} + ... + a_1 + a_0$, which needs at least n additions to be computed correctly for arbitrary $a_n, a_{n-1}, ..., a_0$.)

5. For simplicity, we check each of the three topologies separately.

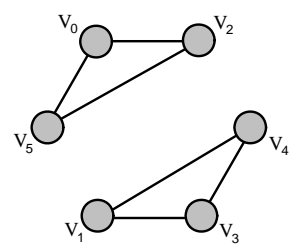

The adjacency matrix of a graph with the ring topology must be, of course, symmetric, and each of its rows must have exactly two 1's, both not on the main diagonal to avoid loops. These necessary conditions are not sufficient because they do not guarantee connectivity of the graph, as the following example demonstrates.

$$\begin{bmatrix} 0 & 0 & 1 & 0 & 0 & 1 \\ 0 & 0 & 0 & 1 & 1 & 0 \\ 1 & 0 & 0 & 0 & 0 & 1 \\ 0 & 1 & 0 & 0 & 1 & 0 \\ 0 & 1 & 0 & 1 & 0 & 0 \\ 1 & 0 & 1 & 0 & 0 & 0 \end{bmatrix}$$

The following brute-force algorithm follows the 1's in a given matrix indicating two edges incident with a vertex: one for the edge entering it and the other leaving the vertex, making sure the cycle closes at the starting vertex only after visiting all the other vertices of the graph.

Start by scanning row 0 to verify that it has exactly two 1's in columns we denote j_1 and j_{n-1} so that $0 < j_1 < j_{n-1}$. If it is not the case, stop: the matrix is not the adjacency matrix of a graph with the ring topology. If it is the case, mark column 0 as that of a visited vertex and proceed to row j_1. ($0 - j_1$ is the first edge of the cycle being traversed.) Check that $A[j_1, 0] = 1$ and find the unmarked column $j_2 \neq j_1$ with the only other 1 in this row. If this is impossible to do, stop; otherwise, mark column j_1 as that of a visited vertex and proceed to row j_2. ($j_1 - j_2$ is the second edge of the cycle being traversed.) Continue in this fashion until the row corresponding to the only remaining unmarked vertex needs to be processed. This must be row j_{n-1}, where j_{n-1} was found on the first iteration of the algorithm. The two 1's in row j_{n-1} must be in columns j_{n-2} (of the vertex from which vertex j_{n-1} was reached) and 0 (to close the cycle).

The time efficiency of the algorithm is $O(n^2)$, because it checks all the elements of an $n \times n$ matrix in the worst case.

Note: It is not difficult to prove that a graph has the ring topology if and only if all its vertices have degree 2 while having no loops, and it is connected. Hence the problem can also be solved by the obvious checking of the first condition and checking the graph's connectivity by one of the two standard algorithms for doing that: depth-first search or breadth-first search, which are discussed in Section 3.5 of the book. The above algorithm mimics, in fact, the first of these alternatives.

The adjacency matrix of a graph with the star topology contains only 0's except some row j_0 and column j_0 with all 1's except $A[j_0, j_0]$, the element on the main diagonal. Hence a brute-force algorithm can start by scanning row 0

to check whether it contains all 1's except in column 0 or it contains a single 1 in some column $j_0 > 0$. In the former case, every subsequent row $i = 1, 2, ..., n-1$ must contain a single 1 in column 0 (i.e., $A[i, 0] = 1$ and $A[i, j] = 0$ for $j = 1, ..., n-1$). In the latter case, every subsequent row $i = 1, 2, ..., n-1$ except $i = j_0$ is checked for the same properties as row 0 (i.e., $A[i, j_0] = 1$ and $A[i, j] = 0$ for $j = 0, 1, ..., n-1$, $j \neq j_0$), whereas row j_0 must contain only 1's except the element on its main diagonal (i.e., $A[j_0, , j_0] = 0$ and $A[j_0, j] = 1$ for $j = 0, 1, ..., n-1$, $j \neq j_0$). Obviously, the algorithm's time efficiency is also $O(n^2)$.

Finally, the adjacency matrix of a graph with the fully connected mesh topology contains only 1's except 0's on its main diagonal. Checking this property by scanning rows (or columns) of the matrix requires $O(n^2)$ time as well.

6. Tilings of an 8×8 board with straight tetrominoes, square tetrominoes, L-tetrominoes, and T-tetrominoes are shown below. It is impossible to cover an 8×8 board with Z-tetrominoes. Indeed, putting such a tile to cover a corner of the board makes it necessary to continue putting two more tiles along the boarder with no possibility to cover the two remaining squares

in the first row.

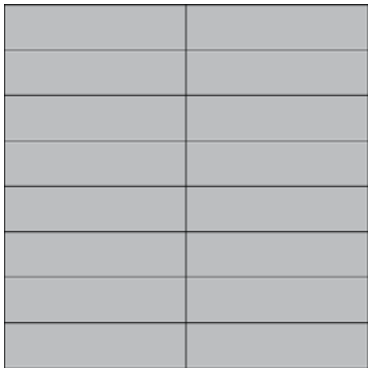

(a)

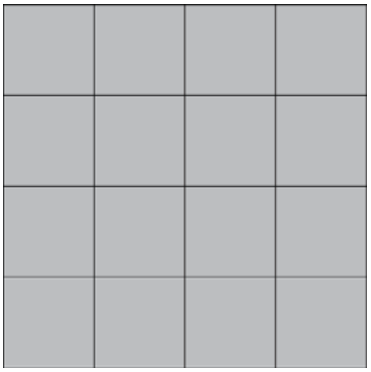

(b)

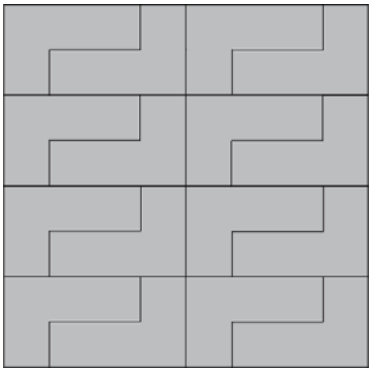

(c)

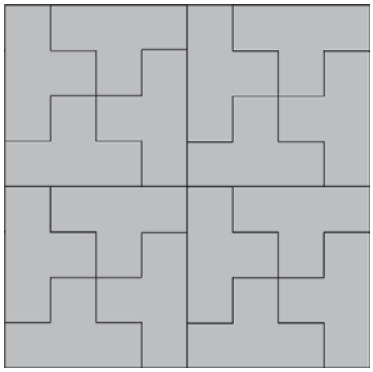

(d)

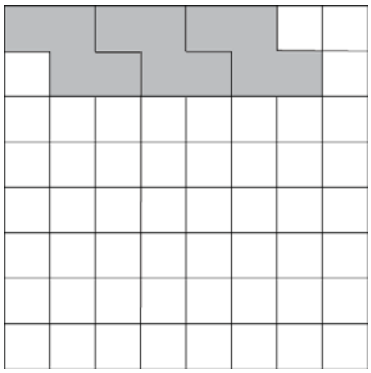

(e)

Tiling a chessboard with (a) straight tetrominoes; (b) square tetrominoes; (c) L-tetrominoes; (d) T-tetrominoes; (e) Z-tetrominoes (failed)

Note: Tiling with tetrominoes is discussed, among other types of polyominoes, by their inventor S. W. Golomb in his monograph *Polyominoes: Puzzles, Patterns, Problems, and Packings.* Revised and expanded second edition, Princeton University Press, Princeton, NJ, 1994.

7. a. Number the coin stacks from 1 to n. Starting with the first stack, repeat the following. If the current stack is not the last one, take any coin from the stack and weigh it: if it weighs 11 grams, this stack contains the fake coins and algorithm stops; if the coin weighs 10 grams, proceed to the next stack. If the last stack is reached, it must be the one with the fake coins and none of its coins need to be weighed. In the worst case (the stack of the fake coins is the last one), the algorithm makes $n-1$ weighings, which puts it in the $\Theta(n)$ class.

   b. The problem can be solved in one weighing. Number the coin stacks from 1 to n. Take one coin from the first stack, two coins from the second, and so on until all n coins are taken from the last stack. Weigh all these coins together. The difference between this weight and $10n(n+1)/2 = 5n(n+1)$, the weight of $(1+2+...+n) = n(n+1)/2$ genuine coins, indicates the number of the fake coins weighed, which is equal to the number of the stack with the fake coins. For example, if $n = 10$ and the selected coins weigh 553 grams, 3 coins are fake and hence it is the third stack that contains the fake coins.

   Note: Finding a stack of fake coins in one weighing is a well-known puzzle, which has been included in many collections of brain teasers.

8.

$$
\begin{array}{c|ccccccc}
 & E & X & \mathbf{A} & M & P & L & E \\
A & X & \mathbf{E} & M & P & L & E \\
A & E & X & M & P & L & \mathbf{E} \\
A & E & E & M & P & \mathbf{L} & X \\
A & E & E & L & P & \mathbf{M} & X \\
A & E & E & L & M & \mathbf{P} & X \\
A & E & E & L & M & P & X
\end{array}
$$

9. Selection sort is not stable: In the process of exchanging elements that are not adjacent to each other, the algorithm can reverse an ordering of equal elements. The list $2'$, $2''$, 1 is such an example.

10. Yes. Both operations—finding the smallest element and swapping it—can be done as efficiently with a linked list as with an array.

11. E, X, A, M, P, L, E

$$
\begin{array}{ccccccccccc}
E & \overset{?}{\leftrightarrow} & X & \overset{?}{\leftrightarrow} & A & & M & & P & & L & & E \\
E & & A & & X & \overset{?}{\leftrightarrow} & M & & P & & L & & E \\
E & & A & & M & & X & \overset{?}{\leftrightarrow} & P & & L & & E \\
E & & A & & M & & P & & X & \overset{?}{\leftrightarrow} & L & & E \\
E & & A & & M & & P & & L & & X & \overset{?}{\leftrightarrow} & E \\
E & & A & & M & & P & & L & & E & & |X \\
E & \overset{?}{\leftrightarrow} & A & & M & & P & & L & & E & & \\
A & & E & \overset{?}{\leftrightarrow} & M & \overset{?}{\leftrightarrow} & P & \overset{?}{\leftrightarrow} & L & & E & & \\
A & & E & & M & & L & & P & \overset{?}{\leftrightarrow} & E & & \\
A & & E & & M & & L & & E & & |P & & \\
A & \overset{?}{\leftrightarrow} & E & \overset{?}{\leftrightarrow} & M & \overset{?}{\leftrightarrow} & L & & E & & & & \\
A & & E & & L & & M & \overset{?}{\leftrightarrow} & E & & & & \\
A & & E & & L & & E & & |M & & & & \\
A & \overset{?}{\leftrightarrow} & E & \overset{?}{\leftrightarrow} & L & \overset{?}{\leftrightarrow} & E & & & & & & \\
A & & E & & E & & |L & & & & & & \\
A & \overset{?}{\leftrightarrow} & E & \overset{?}{\leftrightarrow} & E & \overset{?}{\leftrightarrow} & L & & & & & &
\end{array}
$$

The algorithm can be stopped here (see the next question).

12. a. Pass i $(0 \le i \le n-2)$ of bubble sort can be represented by the following diagram:

$$A_0, ..., A_j \overset{?}{\leftrightarrow} A_{j+1}, ..., A_{n-i-1} \le | \underbrace{A_{n-i} \le \cdots \le A_{n-1}}_{\text{in their final positions}}$$

If there are no swaps during this pass, then

$$A_0 \le A_1 \le \cdots \le A_j \le A_{j+1} \le \cdots \le A_{n-i-1},$$

with the larger (more accurately, not smaller) elements in positions $n-i$ through $n-1$ being sorted during the previous iterations.

b. Here is a pseudocode for the improved version of bubble sort:

Algorithm *BetterBubbleSort*$(A[0..n-1])$
//The algorithm sorts array $A[0..n-1]$ by improved bubble sort
//Input: An array $A[0..n-1]$ of orderable elements
//Output: Array $A[0..n-1]$ sorted in ascending order
count $\leftarrow n-1$ //number of adjacent pairs to be compared
sflag $\leftarrow$ **true** //swap flag
while *sflag* **do**

```
sflag ← false
for j ← 0 to count−1 do
    if A[j + 1] < A[j]
        swap A[j] and A[j + 1]
        sflag ← true
count ← count −1
```

c. The worst-case inputs will be strictly decreasing arrays. For them, the improved version will make the same comparisons as the original version, which was shown in the text to be quadratic.

13. Bubble sort is stable. It follows from the fact that it swaps adjacent elements only, provided $A[j+1] < A[j]$.

14. Here is a simple and efficient (in fact, optimal) algorithm for this problem: Starting with the first and ending with the last light disk, swap it with each of the i ($1 \le i \le n$) dark disks to the left of it. The ith iteration of the algorithm can be illustrated by the following diagram, in which 1s and 0s correspond to the dark and light disks, respectively.

$$\underbrace{00..0}_{i-1}\underbrace{11..1}_{i-1}\mathbf{1}010..10 \quad \Rightarrow \quad \underbrace{00..0}_{i}\mathbf{0}\underbrace{11..11}_{i}10..10$$

The total number of swaps made is equal to $\sum_{i=1}^{n} i = n(n+1)/2$.

The problem can also be solved by mimicking the swaps made by bubble sort in sorting the array of 1's and 0's representing the dark and light disks, respectively.

Exercises 3.2

1. Find the number of comparisons made by the sentinel version of sequential search

   a. in the worst case.

   b. in the average case if the probability of a successful search is p ($0 \leq p \leq 1$).

2. As shown in Section 2.1, the average number of key comparisons made by sequential search (without a sentinel, under standard assumptions about its inputs) is given by the formula

$$C_{avg}(n) = \frac{p(n+1)}{2} + n(1-p),$$

   where p is the probability of a successful search. Determine, for a fixed n, the values of p ($0 \leq p \leq 1$) for which this formula yields the largest value of $C_{avg}(n)$ and the smallest value of $C_{avg}(n)$.

3. *Gadget testing* A firm wants to determine the highest floor of its n-story headquarters from which a gadget can fall without breaking. The firm has two identical gadgets to experiment with. If one of them gets broken, it can not be repaired, and the experiment will have to be completed with the remaining gadget. Design an algorithm in the best efficiency class you can to solve this problem.

4. Determine the number of character comparisons made by the brute-force algorithm in searching for the pattern `GANDHI` in the text

   `THERE_IS_MORE_TO_LIFE_THAN_INCREASING_ITS_SPEED`

   (Assume that the length of the text—it is 47 characters long—is known before the search starts.)

5. How many comparisons (both successful and unsuccessful) are made by the brute-force string-matching algorithm in searching for each of the following patterns in the binary text of 1000 zeros?

   a. 00001 b. 10000 c. 01010

6. Give an example of a text of length n and a pattern of length m that constitutes the worst-case input for the brute-force string-matching algorithm. Exactly how many character comparisons are made for such input?

7. In solving the string-matching problem, would there be any advantage in comparing pattern and text characters right-to-left instead of left-to-right?

8. Consider the problem of counting, in a given text, the number of substrings that start with an A and end with a B. (For example, there are four such substrings in CABAAXBYA.)

   (a) Design a brute-force algorithm for this problem and determine its efficiency class.

   (b) Design a more efficient algorithm for this problem [Gin04].

9. Write a visualization program for the brute-force string-matching algorithm.

10. *Word Find* A popular diversion in the United States, "word find" (or "word search") puzzles ask the player to find each of a given set of words in a square table filled with single letters. A word can read horizontally (left or right), vertically (up or down), or along a 45 degree diagonal (in any of the four directions), formed by consecutively adjacent cells of the table; it may wrap around the table's boundaries but it must read in the same direction with no zigzagging. The same cell of the table may be used in different words, but, in a given word, the same cell may be used no more than once. Write a computer program for solving this puzzle.

11. *Battleship game* Write a program for playing Battleship (a classic strategy game) on the computer which is based on a version of brute-force pattern matching. The rules of the game are as follows. There are two opponents in the game (in this case, a human player and the computer). The game is played on two identical boards (10-by-10 tables of squares) on which each opponent places his or her ships, not seen by the opponent. Each player has five ships, each of which occupies a certain number of squares on the board: a destroyer (2 squares), a submarine (3 squares), a cruiser (3 squares), a battleship (4 squares), and an aircraft carrier (5 squares). Each ship is placed either horizontally or vertically, with no two ships touching each other. The game is played by the opponents taking turns "shooting" at each other's ships. A result of every shot is displayed as either a hit or a miss. In case of a hit, the player gets to go again and keeps playing until this player misses. The goal is to sink all the opponent's ships before the opponent succeeds in doing it first. (To sink a ship, all squares occupied by the ship must be hit.)

Hints to Exercises 3.2

1. Modify the analysis of the algorithm's version in Section 2.1.
2. As a function of p, what kind of function is C_{avg}?
3. Solve a simpler problem with a single gadget first. Then design a better than linear algorithm for the problem with two gadgets.
4. The content of this quote from Mahatma Gandhi is more thought provoking than this drill.
5. For each input, one iteration of the algorithm yields all the information you need to answer the question.
6. It will suffice to limit your search for an example to binary texts and patterns.
7. The answer, surprisingly, is yes.
8. a. For a given occurrence of A in the text, what are the substrings you need to count?

   b. For a given occurrence of B in the text, what are the substrings you need to count?
9. You may use either bit strings or a natural language text for the visualization program. It would be a good idea to implement, as an option, a search for all occurrences of a given pattern in a given text.
10. Test your program thoroughly. Be especially careful about the possibility of words read diagonally with wrapping around the table's border.
11. A (very) brute-force algorithm can simply shoot at adjacent feasible cells starting at, say, one of the corners of the board. Can you suggest a better strategy? (You can investigate relative efficiencies of different strategies by making two programs implementing them play each other.) Is your strategy better than the one that shoots at randomly generated cells of the opponent's board?

Solutions to Exercises 3.2

1. a. $C_{worst}(n) = n + 1$.

   b. $C_{avg}(n) = \frac{(2-p)(n+1)}{2}$. In the manner almost identical to the analysis in Section 2.1, we obtain

$$\begin{aligned} C_{avg}(n) &= [1 \cdot \frac{p}{n} + 2 \cdot \frac{p}{n} + \cdots + i \cdot \frac{p}{n} + \cdots + n \cdot \frac{p}{n}] + (n+1) \cdot (1-p) \\ &= \frac{p}{n}[1 + 2 + ... + i + \cdots + n] + (n+1)(1-p) \\ &= \frac{p}{n}\frac{n(n+1)}{2} + (n+1)(1-p) = \frac{(2-p)(n+1)}{2}. \end{aligned}$$

2. The expression

$$\tfrac{p(n+1)}{2} + n(1-p) = p\tfrac{n+1}{2} + n - np = n - p(n - \tfrac{n+1}{2}) = n - \tfrac{n-1}{2}p$$

   is a linear function of p. Since the p's coefficient is negative for $n > 1$, the function is strictly decreasing on the interval $0 \le p \le 1$ from n to $(n+1)/2$. Hence $p = 0$ and $p = 1$ are its maximum and minimum points, respectively, on this interval. (Of course, this is the answer we should expect: The average number of comparisons should be the largest when the probability of a successful search is 0, and it should be the smallest when the probability of a successful search is 1.)

3. Drop the first gadget from floors $\lceil\sqrt{n}\rceil$, $2\lceil\sqrt{n}\rceil$, and so on until either the floor $i\lceil\sqrt{n}\rceil$ a drop from which makes the gadget malfunction is reached or no such floor in this sequence is encountered before the top of the building is reached. In the former case, the floor to be found is higher than $(i-1)\lceil\sqrt{n}\rceil$ and lower than $i\lceil\sqrt{n}\rceil$. So, drop the second gadget from floors $(i-1)\lceil\sqrt{n}\rceil + 1$, $(i-1)\lceil\sqrt{n}\rceil + 2$, and so on until the first floor a drop from which makes the gadget malfunction is reached. The floor immediately preceding that floor is the floor in question. If no drop in the first-pass sequence resulted in the gadget's failure, the floor in question is higher than $i\lceil\sqrt{n}\rceil$, the last tried floor of that sequence. Hence, continue the successive examination of floors $i\lceil\sqrt{n}\rceil + 1$, $i\lceil\sqrt{n}\rceil + 2$, and so on until either a failure is registered or the last floor is reached. The number of times the two gadgets are dropped doesn't exceed $\lceil\sqrt{n}\rceil + \lceil\sqrt{n}\rceil$, which puts it in $O(\sqrt{n})$.

4. 43 comparisons.
   The algorithm will make $47 - 6 + 1 = 42$ trials: In the first one, the G of the pattern will be aligned against the first T of the text; in the last one, it will be aligned against the last space. On each but one trial, the algorithm will make one unsuccessful comparison; on one trial—when the G of the pattern is aligned against the G of the text —it will make two

comparisons. Thus, the total number of character comparisons will be $41 \cdot 1 + 1 \cdot 2 = 43$.

5. a. For the pattern `00001`, the algorithm will make four successful and one unsuccessful comparison on each of its trials and then shift the pattern one position to the right:

```
0 0 0 0 0 0                                 0 0 0 0 0
0 0 0 0 1
  0 0 0 0 1
                etc.
                                            0 0 0 0 1
```

The total number of character comparisons will be $C = 5 \cdot 996 = 4980$.

b. For the pattern `10000`, the algorithm will make one unsuccessful comparison on each of its trials and then shift the pattern one position to the right:

```
0 0 0 0 0 0                                 0 0 0 0 0
1 0 0 0 0
  1 0 0 0 0
                etc.
                                            1 0 0 0 0
```

The total number of character comparisons will be $C = 1 \cdot 996 = 996$.

c. For the pattern `01010`, the algorithm will make one successful and one unsuccessful comparison on each of its trials and then shift the pattern one position to the right:

```
0 0 0 0 0 0                                 0 0 0 0 0
0 1 0 1 0
  0 1 0 1 0
                etc.
                                            0 1 0 1 0
```

The total number of character comparisons will be $C = 2 \cdot 996 = 1,992$.

6. The text composed of n zeros and the pattern $\underbrace{0 \ldots 0}_{m-1}1$ is an example of the worst-case input. The algorithm will make $m(n - m + 1)$ character comparisons on such input.

7. Comparing pairs of the pattern and text characters righ-to-left can allow farther pattern shifts after a mismatch. This is the main insight the two string matching algorithms discussed in Section 7.2 are based on. (As a specific example, consider searching for the pattern 11111 in the text of one thousand zeros.)

8. a. Note that the number of desired substrings that starts with an A at a given position i $(0 \leq i < n-1)$ in the text is equal to the number of B's to the right of that position. This leads to the following simple algorithm:

   Initialize the count of the desired substrings to 0. Scan the text left to right doing the following for every character except the last one: If an A is encountered, count the number of all the B's following it and add this number to the count of desired substrings. After the scan ends, return the last value of the count.

   For the worst case of the text composed of n A's, the total number of character comparisons is

$$n + (n-1) + \cdots + 2 = n(n+1)/2 - 1 \in \Theta(n^2).$$

   b. Note that the number of desired substrings that ends with a B at a given position i $(0 < i \leq n-1)$ in the text is equal to the number of A's to the left of that position. This leads to the following algorithm:

   Initialize the count of the desired substrings and the count of A's encountered to 0. Scan the text left to right until the text is exhausted and do the following. If an A is encountered, increment the A's count; if a B is encountered, add the current value of the A's count to the desired substring count. After the text is exhausted, return the last value of the desired substring count.

   Since the algorithm makes a single pass through a given text spending constant time on each of its characters, the algorithm is linear.

9. n/a

10. n/a

11. n/a

Exercises 3.3

1. Assuming that *sqrt* takes about ten times longer than each of the other operations in the innermost loop of *BruteForceClosestPoints*, which are assumed to take the same amount of time, estimate how much faster will the algorithm run after the improvement discussed in Section 3.3.

2. Can you design a more efficient algorithm than the one based on the brute-force strategy to solve the closest-pair problem for n points $x_1, ..., x_n$ on the real line?

3. Let $x_1 < x_2 < ... < x_n$ be real numbers representing coordinates of n villages located along a straight road. A post office needs to be built in one of these villages.

   a. Design an efficient algorithm to find the post-office location minimizing the average distance between the villages and the post office.

   b. Design an efficient algorithm to find the post-office location minimizing the maximum distance from a village to the post office.

4. a.▷ There are several alternative ways to define a distance between two points $p_1(x_1, y_1)$ and $p_2(x_2, y_2)$. In particular, the ***Manhattan distance*** is defined as
$$d_M(p_1,\ p_2) = |x_1 - x_2| + |y_1 - y_2|.$$
   Prove that d_M satisfies the following axioms that every distance function must satisfy:

   (i) $d_M(p_1,\ p_2) \geq 0$ for any two points p_1 and p_2 and $d_M(p_1,\ p_2) = 0$ if and only if $p_1 = p_2$;

   (ii) $d_M(p_1, p_2) = d_M(p_2, p_1)$;

   (iii) $d_M(p_1, p_2) \leq d_M(p_1, p_3) + d_M(p_3, p_2)$ for any p_1, p_2, and p_3.

   b. Sketch all the points in the x, y coordinate plane whose Manhattan distance to the origin (0,0) is equal to 1. Do the same for the Euclidean distance.

   c.▷ True or false: A solution to the closest-pair problem does not depend on which of the two metrics—d_E (Euclidean) or d_M (Manhattan)—is used.

5. The ***Hamming distance*** between two strings of equal length is defined as the number of positions at which the corresponding symbols are different. It is named after Richard Hamming (1915–1998), a prominent American scientist and engineer, who introduced it in his seminal paper on error-detecting and error-correcting codes.

(a) Does the Hamming distance satisfy the three axioms of a distance metric listed in Problem 4?

(b) What is the time efficiency class of the brute-force algorithm for the closest-pair problem if the points in question are strings of m symbols long and the distance between two of them is measured by the Hamming distance?

6. ▷ *Odd pie fight* There are $n \geq 3$ people positioned in a field (Euclidean plane) so that each has a unique nearest neighbor. Each person has a cream pie. At a signal, everybody hurls his or her pie at the nearest neighbor. Assuming that n is odd and that nobody can miss his or her target, true or false: There always remains at least one person not hit by a pie? [Car79].

7. The closest-pair problem can be posed in k-dimensional space in which the Euclidean distance between two points $p'(x'_1, ..., x'_k)$ and $p''(x''_1, ..., x''_k)$ is defined as

$$d(p', p'') = \sqrt{\sum_{s=1}^{k} (x'_s - x''_s)^2}.$$

What is the time-efficiency class of the brute-force algorithm for the k-dimensional closest-pair problem?

8. Find the convex hulls of the following sets and identify their extreme points (if they have any).
a. a line segment
b. a square
c. the boundary of a square
d. a straight line

9. Design a linear-time algorithm to determine two extreme points of the convex hull of a given set of $n > 1$ points in the plane.

10. What modification needs to be made in the brute-force algorithm for the convex-hull problem to handle more than two points on the same straight line?

11. Write a program implementing the brute-force algorithm for the convex-hull problem.

12. Consider the following small instance of the linear programming problem:

$$\begin{array}{rl} \text{maximize} & 3x + 5y \\ \text{subject to} & x + y \leq 4 \\ & x + 3y \leq 6 \\ & x \geq 0, \;\; y \geq 0 \end{array}$$

a. Sketch, in the Cartesian plane, the problem's ***feasible region*** defined as the set of points satisfying all the problem's constraints.

b. Identify the region's extreme points.

c. Solve this optimization problem by using the following theorem: A linear programming problem with a nonempty bounded feasible region always has a solution, which can be found at one of the extreme points of its feasible region.

Hints to Exercises 3.3

1. You may want to consider two versions of the answer: without taking into account the comparison and assignments in the algorithm's innermost loop and with them.

2. Sorting n real numbers can be done in $O(n \log n)$ time.

3. a. Solving the problem for $n = 2$ and $n = 3$ should lead you to the critical insight.

   b. Where would you put the post office if it would not have to be at one of the village locations?

4. a. Check requirements (i)–(iii) by using basic properties of absolute values.

   b. For the Manhattan distance, the points in question are defined by the equation $|x-0|+|y-0| = 1$. You can start by sketching the points in the positive quadrant of the coordinate system (i.e., the points for which $x, y \geq 0$) and then sketch the rest by using the symmetries.

   c. The assertion is false. You can choose, say, $p_1(0,0)$ and $p_2(1,0)$ and find p_3 to complete a counterexample.

5. a. Prove that the Hamming distance does satisfy the three axioms of a distance metric.

   b. Your answer should include two parameters.

6. True; prove it by mathematical induction.

7. Your answer should be a function of two parameters: n and k. A special case of this problem (for $k = 2$) was solved in the text.

8. Review the examples given in the section.

9. Some of the extreme points of a convex hull are easier to find than others.

10. If there are other points of a given set on the straight line through p_i and p_j, which of all these points need to be preserved for further processing?

11. Your program should work for any set of n distinct points, including sets with many colinear points.

12. a. The set of points satisfying inequality $ax + by \leq c$ is the half-plane of the points on one side of the straight line $ax + by = c$, including all the points on the line itself. Sketch such a half-plane for each of the inequalities and find their intersection.

    b. The extreme points are the vertices of the polygon obtained in part (a).

c. Compute and compare the values of the objective function at the extreme points.

Solutions to Exercises 3.3

1. If we take into account only the arithmetical operations involved into computing the Euclidean distance between two points versus computing its square, we will end up with the following estimate of the time ratio (both for the algorithm's innermost loop and the entire algorithm): $(2+3+10)/(2+3) = 3$.

If we also take into account the comparison and assignment, we get the time ratio estimate as $(2+3+10+2)/(2+3+2) \approx 2.4$.

2. Sort the numbers in ascending order, compute the differences between adjacent numbers in the sorted list, and find the smallest such difference. If sorting is done in $O(n \log n)$ time, the running time of the entire algorithm will be in
$$O(n \log n) + \Theta(n) + \Theta(n) = O(n \log n).$$

3. a. If we put the post office at location x_i, the average distance between it and all the points $x_1 < x_2 < ... < x_n$ is given by the formula $\frac{1}{n}\sum_{j=1}^{n} |x_j - x_i|$. Since the number of points n stays the same, we can ignore the multiple $\frac{1}{n}$ and minimize $\sum_{j=1}^{n} |x_j - x_i|$. We'll have to consider the cases of even and odd n separately.

Let n be even. Consider first the case of $n = 2$. The sum $|x_1 - x| + |x_2 - x|$ is equal to $x_2 - x_1$, the length of the interval with the endpoints at x_1 and x_2, for any point x of this interval (including the endpoints), and it is larger than $x_2 - x_1$ for any point x outside of this interval. This implies that for any even n, the sum

$$\sum_{j=1}^{n} |x_j - x| = [|x_1 - x| + |x_n - x|] + [|x_2 - x| + |x_{n-1} - x|] + \cdots + [|x_{n/2} - x| + |x_{n/2+1} - x|]$$

is minimized when x belongs to each of the intervals $[x_1, x_n] \supset [x_2, x_{n-1}] \supset ... \supset [x_{n/2}, x_{n/2+1}]$. If x must be one of the points given, either $x_{n/2}$ or $x_{n/2+1}$ solves the problem.

Let $n > 1$ be odd. Then, the sum $\sum_{j=1}^{n} |x_j - x|$ is minimized when $x = x_{\lceil n/2 \rceil}$, the point for which the number of the given points to the left of it is equal to the number of the given points to the right of it.

Note that the point $x_{\lceil n/2 \rceil}$—the $\lceil n/2 \rceil$th smallest called the *median*—solves the problem for even n's as well. For a sorted list implemented as an array, the median can be found in $\Theta(1)$ time by simply returning the $\lceil n/2 \rceil$th element of the array. (Section 5.6 provides a more general discussion of algorithms for computing the median.)

b. Assuming that the points $x_1, x_2, ..., x_n$ are given in increasing order, the answer is the point x_i that is the closest to $m = (x_1 + x_n)/2$, the middle point between x_1 and x_n. (The middle point would be the obvious solution if the

post-post office didn't have to be at one of the given locations.) Indeed, if we put the post office at any location x_i to the left of m, the longest distance from a village to the post office would be $x_n - x_i$; this distance is minimal for the rightmost among such points. If we put the post office at any location x_i to the right of m, the longest distance from a village to the post office would be $x_i - x_1$; this distance is minimal for the leftmost among such points.

Algorithm *PostOffice1*(P)
//Input: List P of n $(n \geq 2)$ points $x_1, x_2, ..., x_n$ in increasing order
//Output: Point x_i that minimizes $\max\limits_{1 \leq j \leq n} |x_j - x_i|$ among all $x_1, x_2, ..., x_n$
$m \leftarrow (x_1 + x_n)/2$
$i \leftarrow 1$
while $x_i < m$ **do**
    $i \leftarrow i + 1$
if $x_i - x_1 < x_n - x_{i-1}$
    return x_i
else return x_{i-1}

The time efficiency of this algorithm is $O(n)$.

4. a. For $d_M(p_1, p_2) = |x_1 - x_2| + |y_1 - y_2|$, we have the following:

(i) $d_M(p_1, p_2) = |x_1 - x_2| + |y_1 - y_2| \geq 0$ and $d_M(p_1, p_2) = 0$ if and only if both $x_1 = x_2$ and $y_1 = y_2$, i.e., P_1 and P_2 coincide.

(ii) $d_M(p_1, p_2) = |x_1 - x_2| + |y_1 - y_2| = |x_2 - x_1| + |y_2 - y_1|$
$= d_M(p_2, p_1)$.

(iii) $d_M(p_1, p_2) = |x_1 - x_2| + |y_1 - y_2|$
$= |(x_1 - x_3) + (x_3 - x_2)| + |(y_1 - y_3) + (y_3 - y_2)|$
$\leq |x_1 - x_3| + |x_3 - x_2| + |y_1 - y_3| + |y_3 - y_2| = d(p_1, p_3) + d(p_3, p_2)$.

b. For the Manhattan distance, the points in question are defined by the equation

$$|x - 0| + |y - 0| = 1, \text{ i.e., } |x| + |y| = 1.$$

The graph of this equation is the boundary of the square with its vertices at $(1, 0)$, $(0, 1)$, $(-1, 0)$, and $(-1, -1)$.

For the Euclidean distance, the points in question are defined by the equation

$$\sqrt{(x - 0)^2 + (y - 0)^2} = 1, \text{ i.e., } x^2 + y^2 = 1.$$

The graph of this equation is the circumference of radius 1 and the center at $(0, 0)$.

c. False. Consider points $p_1(0,0)$, $p_2(1,0)$, and, say, $p_3(\frac{1}{2}, \frac{3}{4})$. Then

$$d_E(p_1, p_2) = 1 \text{ and } d_E(p_3, p_1) = d_E(p_3, p_2) = \sqrt{\left(\frac{1}{2}\right)^2 + \left(\frac{3}{4}\right)^2} < 1.$$

Therefore, for the Euclidean distance, the two closest points are either p_1 and p_3 or p_2 and p_3. For the Manhattan distance, we have

$$d_M(p_1, p_2) = 1 \text{ and } d_M(p_3, p_1) = d_M(p_3, p_2) = \frac{1}{2} + \frac{3}{4} = \frac{5}{4} > 1.$$

Therefore, for the Manhattan distance, the two closest points are p_1 and p_2.

5. a. Since the first two axioms of a metric is obviously satisfied for the Hamming distance, only the third one—the triangle inequality—needs a proof. It can be obtained by mathematical induction on the string length m. If $m = 1$, the inequality $d_H(S_1, S_2) \leq d_H(S_1, S_3) + d_H(S_3, S_2)$ holds for any one-character strings S_1, S_2, and S_3: if $S_1 = S_2$, the left-hand side is equal to 0; if $S_1 \neq S_2$, the left-hand side is equal to 1 and the right-hand side is greater than or equal to 1 because S_3 cannot be the same as both S_1 and S_2. For the inductive step, assume that the triangle inequality holds for any three strings of length m and consider three arbitrary strings $S_i = S_i^{'} c_i$, where $i = 1, 2, 3$ and $S_i^{'}$'s are strings of length m and c_i's are their last characters. Then

$$\begin{aligned} d_H(S_1, S_2) &= d_H(S_1^{'}, S_2^{'}) + d_H(c_1, c_2) \\ &\leq d_H(S_1^{'}, S_3^{'}) + d_H(S_3^{'}, S_2^{'}) + d_H(c_1, c_3) + d_H(c_3, c_2) \\ &= [d_H(S_1^{'}, S_3^{'}) + d_H(c_1, c_3)] + [d_H(S_3^{'}, S_2^{'}) + d_H(c_3, c_2)] \\ &= d_H(S_1, S_3) + d_H(S_3, S_2). \end{aligned}$$

b. Since the basic operation of the algorithm is comparing two characters in the strings of length m, the worst-case time efficiency class will be $\Theta(mn^2)$.

6. We'll prove by induction that there will always remain at least one person not hit by a pie. The basis step is easy: If $n = 3$, the two persons with the smallest pairwise distance between them throw at each other, while the third person throws at one of them (whoever is closer). Therefore, this third person remains "unharmed".
For the inductive step, assume that the assertion is true for odd $n \geq 3$, and consider $n + 2$ persons. Again, the two persons with the smallest pairwise distance between them (the closest pair) throw at each other.

Consider two possible cases as follows. If the remaining n persons all throw at one another, at least one of them remains "unharmed" by the inductive assumption. If at least one of the remaining n persons throws at one of the closest pair, among the remaining $n-1$ persons, at most $n-1$ pies are thrown at one another, and hence at least one person must remain "unharmed" because there is not enough pies to hit everybody in that group. This completes the proof.

Note: The problem is from the paper by L. Carmony titled "Odd pie fights," *Mathematics Teacher*, vol. 72, no. 1, 1979, 61–64.

7. The number of squarings will be

$$\begin{aligned} C(n,k) &= \sum_{i=1}^{n-1}\sum_{j=i+1}^{n}\sum_{s=1}^{k} 1 = \sum_{i=1}^{n-1}\sum_{j=i+1}^{n} k = k\sum_{i=1}^{n-1}(n-i) \\ &= k[(n-1)+(n-2)+\cdots+1] = \frac{k(n-1)n}{2} \in \Theta(kn^2). \end{aligned}$$

8. a. The convex hull of a line segment is the line segment itself; its extreme points are the endpoints of the segment.

   b. The convex hull of a square is the square itself; its extreme points are the four vertices of the square.

   c. The convex hull of the boundary of a square is the region comprised of the points within that boundary and on the boundary itself; its extreme points are the four vertices of the square.

   d. The convex hull of a straight line is the straight line itself. It doesn't have any extreme points.

9. Find the point with the smallest x coordinate; if there are several such points, find the one with the smallest y coordinate among them. Similarly, find the point with the largest x coordinate; if there are several such points, find the one with the largest y coordinate among them. (Note that it's more efficient to look for the smallest and largest x coordinates on the same pass through the list of the points given. While it does not change the linear efficiency class of the algorithm, it can reduce the total number of comparisons to about $1.5n$.)

10. If there are other points of a given set on the straight line through p_i and p_j (while all the other points of the set lie on the same side of the line), a line segment of the convex hull's boundary will have its end points at the two farthest set points on the line. All the other points on the line can be eliminated from further processing.

11. n/a

12. a.

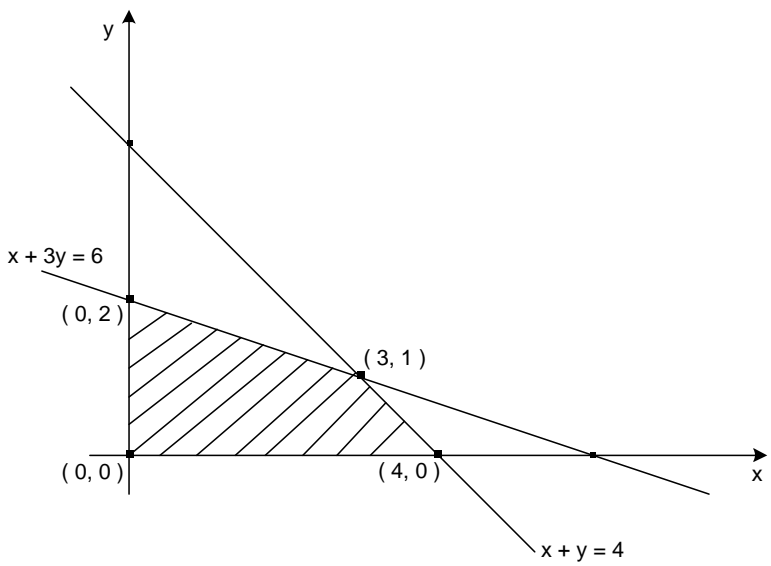

Here is a sketch of the feasible region in question:

b. The extreme points are: $(0, 0)$, (4,0), (3,1), and (0,2).

c.

Extreme point	Value of $3x + 5y$
(0,0)	0
(4,0)	12
(3,1)	14
(0,2)	10

So, the optimal solution is (3, 1), with the maximum value of $3x + 5y$ equal to 14. (Note: This instance of the linear programming problem is discussed further in Section 10.1.)

Exercises 3.4

1. a. Assuming that each tour can be generated in constant time, what will be the efficiency class of the exhaustive-search algorithm outlined in the text for the traveling salesman problem?

   b. If this algorithm is programmed on a computer that makes 10 billion additions per second, estimate the maximum number of cities for which the problem can be solved in (i) one hour. (ii) 24-hours. (iii) one year. (iv) one century.

2. Outline an exhaustive-search algorithm for the Hamiltonian circuit problem.

3. Outline an algorithm to determine whether a connected graph represented by its adjacency matrix has a Eulerian circuit. What is the efficiency class of your algorithm?

4. Complete the application of exhaustive search to the instance of the assignment problem started in the text.

5. Give an example of the assignment problem whose optimal solution does not include the smallest element of its cost matrix.

6. Consider the ***partition problem***: given n positive integers, partition them into two disjoint subsets with the same sum of their elements. (Of course, the problem does not always have a solution.) Design an exhaustive search algorithm for this problem. Try to minimize the number of subsets the algorithm needs to generate.

7. Consider the ***clique problem:*** given a graph G and a positive integer k, determine whether the graph contains a ***clique*** of size k, i.e., a complete subgraph of k vertices. Design an exhaustive-search algorithm for this problem.

8. Explain how exhaustive search can be applied to the sorting problem and determine the efficiency class of such an algorithm.

9. *Eight-queens problem* Consider the classic puzzle of placing eight queens on an 8×8 chessboard so that no two queens are in the same row or in the same column or on the same diagonal. How many ways are there so that

   a. no two queens are on the same square?

   b. no two queens are in the same row?

   c. no two queens are in the same row or in the same column?

Also estimate how long it would take to find all the solutions to the problem by exhaustive search based on each of these approaches on a computer capable of checking 10 billion positions per second.

10. A magic square of order n is an arrangement of the integers from 1 to n^2 in an $n \times n$ matrix, with each number occurring exactly once, so that each row, each column, and each main diagonal has the same sum.

    a. Prove that if a magic square of order n exists, the sum in question must be equal to $n(n^2 + 1)/2$.

    b. Design an exhaustive search algorithm for generating all magic squares of order n.

    c. Go to the Internet or your library and find a better algorithm for generating magic squares.

    d. Implement the two algorithms—the exhaustive search and the one you have found—and run an experiment to determine the largest value of n for which each of the algorithms is able to find a magic square of order n in less than 1 minute of your computer's time.

11. *Famous alphametic* A puzzle in which the digits in a correct mathematical expression, such as a sum, are replaced by letters is called ***cryptarithm***; if, in addition, the puzzle's words make sense, it is said to be an ***alphametic***. The most well-known alphametic was published by the renowned British puzzlist Henry E. Dudeney (1857-1930):

$$\begin{array}{r} \text{S E N D} \\ +\ \text{M O R E} \\ \hline \text{M O N E Y} \end{array}$$

    Two conditions are assumed: First, the correspondence between letters and digits is one-to-one, that is each letter represents one digit only and different letters represent different digits. Second, the digit zero does not appear as the left-most digit in any of the numbers. To solve an alphametic means to find which digit each letter represents. Note that a solution's uniqueness cannot be assumed and has to be verified by the solver.

    a. Write a program for solving cryptarithms by exhaustive search. Assume that a given cryptarithm is a sum of two words.

    b. Solve Dudeney'e puzzle the way it was expected to be solved when it was first published in 1924.

Hints to Exercises 3.4

1. a. Identify the algorithm's basic operation and count the number of times it will be executed.

   b. For each of the time amounts given, find the largest value of n for which this limit will not be exceeded.

2. How different is the traveling salesman problem from the problem of finding a Hamiltonian circuit?

3. Your algorithm should check the well-known conditions that are both necessary and sufficient for the existence of a Eulerian circuit in a connected graph.

4. Generate the remaining $4! - 6 = 18$ possible assignments, compute their costs, and find the one with the smallest cost.

5. Make the size of your counterexample as small as possible.

6. Rephrase the problem so that the sum of elements in one subset, rather than two, needs to be checked on each try of a possible partition.

7. Follow the definitions of a clique and of an exhaustive-search algorithm.

8. Try all possible orderings of the elements given.

9. Use common formulas of elementary combinatorics.

10. a. Add all the elements in the magic square in two different ways.

    b. What combinatorial objects do you have to generate here?

11. a. For testing, you may use alphametic collections available on the Internet.

    b. Given the absence of electronic computers in 1924, you must refrain here from using the Internet.

Solutions to Exercises 3.4

1. a. $\Theta(n!)$
   For each tour (a sequence of $n+1$ cities), one needs n additions to compute the tour's length. Hence, the total number of additions $A(n)$ will be n times the total number of tours considered, i.e., $n*\frac{1}{2}(n-1)! = \frac{1}{2}n! \in \Theta(n!)$.

   b. (i) $n_{\max} = 16$; (ii) $n_{\max} = 17$; (iii) $n_{\max} = 19$; (iv) $n_{\max} = 21$.
   Given the answer to part a, we have to find the largest value of n such that
   $$\frac{1}{2}n!10^{-10} \leq t$$
   where t is the time available (in seconds). Thus, for $t = 1\text{hr} = 3.6*10^3\text{sec}$, we get the inequality
   $$n! \leq 2*10^{10}t = 7.2*10^{13}.$$
   The largest value of n for which this inequality holds is 16 (since $16! \approx 2.1*10^{13}$ and $17! \approx 3.6*10^{14}$).

   For the other given values of t, the answers can be obtained in the same manner.

2. The problem of finding a Hamiltonian circuit is very similar to the traveling salesman problem. Generate permutations of n vertices that start and end with, say, the first vertex, and check whether every pair of successive vertices in a current permutation are connected by an edge. If it's the case, the current permutation represents a Hamiltonian circuit, otherwise, a next permutation needs to be generated.

3. A connected graph has a Eulerian circuit if and only if all its vertices have even degrees. An algorithm should check this condition until either an odd vertex is encountered (then a Eulerian circuit doesn't exist) or all the vertices turn out to be even (then a Eulerian circuit must exist). For a graph (with no loops) represented by its $n \times n$ adjacency matrix, the degree of a vertex is the number of ones in the vertex's row. Thus, computing its degree will take the $\Theta(n)$ time, checking whether it's even will take $\Theta(1)$ time, and it will be done between 1 and n times. Hence, the algorithm's efficiency will be in $O(n^2)$.

4. The following assignments were generated in the chapter's text:

$$C = \begin{bmatrix} 9 & 2 & 7 & 8 \\ 6 & 4 & 3 & 7 \\ 5 & 8 & 1 & 8 \\ 7 & 6 & 9 & 4 \end{bmatrix} \qquad \begin{array}{ll} 1,\,2,\,3,\,4 & \text{cost} = 9{+}4{+}1{+}4 = 18 \\ 1,\,2,\,4,\,3 & \text{cost} = 9{+}4{+}8{+}9 = 30 \\ 1,\,3,\,2,\,4 & \text{cost} = 9{+}3{+}8{+}4 = 24 \\ 1,\,3,\,4,\,2 & \text{cost} = 9{+}3{+}8{+}6 = 26 \\ 1,\,4,\,2,\,3 & \text{cost} = 9{+}7{+}8{+}9 = 33 \\ 1,\,4,\,3,\,2 & \text{cost} = 9{+}7{+}1{+}6 = 23 \end{array} \qquad \text{etc.}$$

The remaining ones are

2, 1, 3, 4	cost = 2+6+1+4 = 13
2, 1, 4, 3	cost = 2+6+8+9 = 25
2, 3, 1, 4	cost = 2+3+5+4 = 14
2, 3, 4, 1	cost = 2+3+8+7 = 20
2, 4, 1, 3	cost = 2+7+5+9 = 23
2, 4, 3, 1	cost = 2+7+1+7 = 17
3, 1, 2, 4	cost = 7+6+8+4 = 25
3, 1, 4, 2	cost = 7+6+8+6 = 27
3, 2, 1, 4	cost = 7+4+5+4 = 20
3, 2, 4, 1	cost = 7+4+8+7 = 26
3, 4, 1, 2	cost = 7+7+5+6 = 25
3, 4, 2, 1	cost = 7+7+8+7 = 29
4, 1, 2, 3	cost = 8+6+8+9 = 31
4, 1, 3, 2	cost = 8+6+1+6 = 21
4, 2, 1, 3	cost = 8+4+5+9 = 26
4, 2, 3, 1	cost = 8+4+1+7 = 20
4, 3, 1, 2	cost = 8+3+5+6 = 22
4, 3, 2, 1	cost = 8+3+8+7 = 26

The optimal solution is: Person 1 to Job 2, Person 2 to Job 1, Person 3 to Job 3, and Person 4 to Job 4, with the total (minimal) cost of the assignment being 13.

5. Here is a very simple example:

$$\begin{bmatrix} 1 & 2 \\ 2 & 9 \end{bmatrix}$$

6. Start by computing the sum S of the numbers given. If S is odd, stop because the problem doesn't have a solution. If S is even, generate the subsets until either a subset whose elements' sum is $S/2$ is encountered or no more subsets are left. Note that it will suffice to generate only subsets with no more than $n/2$ elements.

7. Generate a subset of k vertices and check whether every pair of vertices in the subset is connected by an edge. If it's true, stop (the subset is a clique); otherwise, generate the next subset.

8. Generate a permutation of the elements given and check whether they are ordered as required by comparing values of its consecutive elements. If they are, stop; otherwise, generate the next permutation. Since the

number of permutations of n items is equal to $n!$ and checking a permutation requires up to $n-1$ comparisons, the algorithm's efficiency class is in $O(n!(n-1)) = O((n+1)!)$.

9. The number of different positions of eight queens on the 8×8 board is equal to

   a. $C(64, 8) = 4,426,165,368$ if no two queens are on the same square.

   b. $8^8 = 16,777,216$ if no two queens are in the same row.

   c. $8! = 40,320$ if no two queens are in the same row or in the same column.

10. a. Let s be the sum of the numbers in each row of an $n \times n$ magic square. Let us add all the numbers in rows 1 through n. We will get the following equality:

    $$sn = 1+2+\cdots+n^2, \text{ i.e., } sn = \frac{n^2(n^2+1)}{2}, \text{ which implies } s = \frac{n(n^2+1)}{2}.$$

    b. Number positions in an $n \times n$ matrix from 1 through n^2. Generate a permutation of the numbers 1 through n^2, put them in the corresponding positions of the matrix, and check the magic-square equality (proved in part (a)) for every row, every column, and each of the two main diagonals of the matrix.

    c. n/a

    d. n/a

11. a. Since the letter-digit correspondence must be one-to-one and there are only ten distinct decimal digits, the exhaustive search needs to check $P(10, k) = 10!/(10-k)!$ possible substitutions, where k is the number of distinct letters in the input. (The requirement that the first letter of a word cannot represent 0 can be used to reduce this number further.) Thus a program should run in a quite reasonable amount of time on today's computers. Note that rather than checking two cases—with and without a "1-carry"—for each of the decimal positions, the program can check just one equality, which stems from the definition of the decimal number system. For Dudeney's alphametic, for example, this equality is 1000(S+M) + 100(E+O) + 10(N+R) + (D+E) = 10000M + 1000O + 100N + 10E + Y

    b. Here is a "computerless" solution to this classic problem. First, notice that M must be 1. (Since both S and M are not larger than 9, their

sum, even if increased by 1 because of the carry from the hundred column, must be less than 20.) We will have to rely on some further insights into specifics of the problem. The leftmost digits of the addends imply one of the two possibilities: either S + M = 10 + O (if there was no carry from the hundred column) or 1 + S + M = 10 + O (if there was such a carry). First, let us pursue the former of the two possibilities. Since M = 1, S $\leq$ 9 and O $\geq$ 0, the equation S + 1 = 10 + O has only one solution: S = 9 and O = 0. This leaves us with

$$\begin{array}{r} \text{E N D} \\ +\ \text{O R E} \\ \hline \text{N E Y} \end{array}$$

Since we deal here with the case of no carry from the hundreds and E and N must be distinct, the only possibility is a carry from the tens: 1 + E = N and either N + R = 10 + E (if there was no carry from the rightmost column) or 1 + N + R = 10 + E (if there was such a carry). The first combination leads to a contradiction: Substituting 1 + E for N into N + R = 10 + E, we obtain R = 9, which is incompatible with the same digit already represented by S. The second combination of 1 + E = N and 1 + N + R = 10 + E implies, after substituting the first of these equations into the second one, R = 8. Note that the only remaining digit values still unassigned are 2, 3, 4, 5, 6, and 7. Finally, for the righmost column, we have the equation D + E = 10 + Y. But 10 + Y $\geq$ 12, because the smallest unassigned digit value is 2 while D + E $\leq$ 12 because the two largest unassigned digit values are 6 and 7 and E < N. Thus, D + E = 10 + Y = 12. Hence Y = 2 and D + E = 12. The only pair of still unassigned digit values that add up to 12, 5 and 7, must be assigned to E and D, respectively, since doing this the other way (E = 7, D = 5) would imply N = E + 1 = 8, which is already represented by R. Thus, we found the following solution to the puzzle:

$$\begin{array}{r} 9\,5\,6\,7 \\ +\ 1\,0\,8\,5 \\ \hline 1\,0\,6\,5\,2 \end{array}$$

Is this the only solution? To answer this question, we should pursue the carry possibility from the hundred column to the thousand column (see above). Then 1 + S + M = 10 + O or, since M =1, S = 8 + O. But S $\leq$ 9, while 8 + O $\geq$ 10 since O $\geq$ 2. Hence the last equation has no solutions in our domain. This proves that the puzzle has no other solutions.

Exercises 3.5

1.

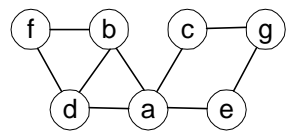

Consider the following graph.

   a. Write down the adjacency matrix and adjacency lists specifying this graph. (Assume that the matrix rows and columns and vertices in the adjacency lists follow in the alphabetical order of the vertex labels.)

   b. Starting at vertex a and resolving ties by the vertex alphabetical order, traverse the graph by depth-first search and construct the corresponding depth-first search tree. Give the order in which the vertices were reached for the first time (pushed onto the traversal stack) and the order in which the vertices became dead ends (popped off the stack).

2. If we define sparse graphs as graphs for which $|E| \in O(|V|)$, which implementation of DFS will have a better time efficiency for such graphs, the one that uses the adjacency matrix or the one that uses the adjacency lists?

3. Let G be a graph with n vertices and m edges.

   a. True or false: All its DFS forests (for traversals starting at different vertices) will have the same number of trees?

   b. True or false: All its DFS forests will have the same number of tree edges and the same number of back edges?

4. Traverse the graph of Problem 1 by breadth-first search and construct the corresponding breadth-first search tree. Start the traversal at vertex a and resolve ties by the vertex alphabetical order.

5. Prove that a cross edge in a BFS tree of an undirected graph can connect vertices only on either the same level or on two adjacent levels of a BFS tree.

6. a. Explain how one can check a graph's acyclicity by using breadth-first search.

   b. Does either of the two traversals—DFS or BFS—always find a cycle faster than the other? If you answer yes, indicate which of them is better and explain why it is the case; if you answer no, give two examples supporting your answer.

7. Explain how one can identify connected components of a graph by using

   a. a depth-first search.

   b. a breadth-first search.

8.

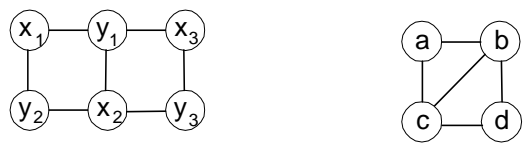

A graph is said to be ***bipartite*** if all its vertices can be partitioned into two disjoint subsets X and Y so that every edge connects a vertex in X with a vertex in Y. (One can also say that a graph is bipartite if its vertices can be colored in two colors so that every edge has its vertices colored in different colors; such graphs are also called ***2-colorable***). For example, graph (i) is bipartite whereas graph (ii) is not.

(i) (ii)

   a. Design a DFS-based algorithm for checking whether a graph is bipartite.
   b. Design a BFS-based algorithm for checking whether a graph is bipartite.

9. Write a program that, for a given graph, outputs

   (a) vertices of each connected component.

   (b) its cycle or a message that the graph is acyclic.

10. One can model a maze by having a vertex for a starting point, a finishing point, dead ends, and all the points in the maze where more than one path can be taken, and then connecting the vertices according to the paths in the maze.

    a.

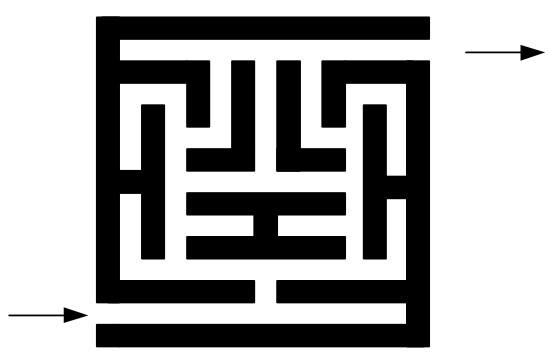

Construct such a graph for the following maze.

b. Which traversal— DFS or BFS— would you use if you found yourself in a maze and why?

11. *Three Jugs* Siméon Denis Poisson (1781–1840), a famous French mathematician and physicist, is said to have become interested in mathematics after encountering some version of the following old puzzle. Given an 8-pint jug full of water and two empty jugs of 5- and 3-pint capacity, get exactly 4 pints of water in one of the jugs by completely filling up and/or emptying jugs into others. Solve this puzzle by using breadth-first search.

Hints to Exercises 3.5

1. a. Use the definitions of the adjacency matrix and adjacency lists given in Section 1.4.

   b. Perform the DFS traversal the same way it is done for another graph in the text (see Fig. 3.10).

2. Compare the efficiency classes of the two versions of DFS for sparse graphs.

3. a. What is the number of such trees equal to?

   b. Answer this question for connected graphs first.

4. Perform the BFS traversal the same way it is done in the text (see Fig. 3.11).

5. You may use the fact that the level of a vertex in a BFS tree indicates the number of edges in the shortest (minimum-edge) path from the root to that vertex.

6. a. What property of a BFS forest indicates a cycle's presence? (The answer is similar to the one for a DFS forest.)

   b. The answer is "no". Find two examples supporting this answer.

7. Given the fact that both traversals can reach a new vertex if and only if it is adjacent to one of the previously visited vertices, which vertices will be visited by the time either traversal halts (i.e., its stack or queue becomes empty)?

8. Use a DFS forest and a BFS forest for parts (a) and (b), respectively.

9. Use either DFS or BFS.

10. a. Follow the instructions of the problem's statement.

    b. Trying both traversals should lead you to a correct answer very fast.

11. You can apply BFS without an explicit sketch of a graph representing the states of the puzzle.

Solutions to Exercises 3.5

1. a. Here are the adjacency matrix and adjacency lists for the graph in question:

$$
\begin{array}{c}
 \\ a \\ b \\ c \\ d \\ e \\ f \\ g
\end{array}
\begin{array}{c}
\begin{array}{ccccccc} a & b & c & d & e & f & g \end{array} \\
\begin{bmatrix}
0 & 1 & 1 & 1 & 1 & 0 & 0 \\
1 & 0 & 0 & 1 & 0 & 1 & 0 \\
1 & 0 & 0 & 0 & 0 & 0 & 1 \\
1 & 1 & 0 & 0 & 0 & 1 & 0 \\
1 & 0 & 0 & 0 & 0 & 0 & 1 \\
0 & 1 & 0 & 1 & 0 & 0 & 0 \\
0 & 0 & 1 & 0 & 1 & 0 & 0
\end{bmatrix}
\end{array}
\qquad
\begin{array}{|c|l}
\hline
a & \to b \to c \to d \to e \\
\hline
b & \to a \to d \to f \\
\hline
c & \to a \to g \\
\hline
d & \to a \to b \to f \\
\hline
e & \to a \to g \\
\hline
f & \to b \to d \\
\hline
g & \to c \to e \\
\hline
\end{array}
$$

b.

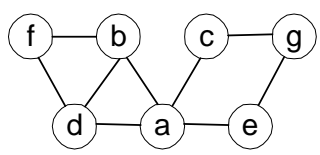

See below: (i) the graph; (ii) the traversal's stack (the first subscript number indicates the order in which the vertex was visited, i.e., pushed onto the stack, the second one indicates the order in which it became a dead-end, i.e., popped off the stack); (iii) the DFS tree (with the tree edges shown with solid lines and the back edges shown with dashed lines).

(i)

$f_{4,1}$ $e_{7,4}$
$d_{3,2}$ $g_{6,5}$
$b_{2,3}$ $c_{5,6}$
$a_{1,7}$

(ii)

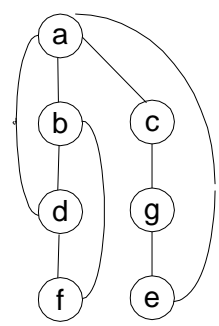

(iii)

2. The time efficiency of DFS is $\Theta(|V|^2)$ for the adjacency matrix representation and $\Theta(|V| + |E|)$ for the adjacency lists representation, respectively. If $|E| \in O(|V|)$, the former remains $\Theta(|V|^2)$ while the latter becomes $\Theta(|V|)$. Hence, for sparse graphs, the adjacency lists version of DFS is more efficient than the adjacency matrix version.

3. a. The number of DFS trees is equal to the number of connected components of the graph. Hence, it will be the same for all DFS traversals of the graph.

b. For a connected (undirected) graph with $|V|$ vertices, the number of

tree edges $|E^{(tree)}|$ in a DFS tree will be $|V|-1$ and, hence, the number of back edges $|E^{(back)}|$ will be the total number of edges minus the number of tree edges: $|E|-(|V|-1) = |E|-|V|+1$. Therefore, it will be independent from a particular DFS traversal of the same graph. This observation can be extended to an arbitrary graph with $|C|$ connected components by applying this reasoning to each of its connected components:

$$|E^{(tree)}| = \sum_{c=1}^{|C|} |E_c^{(tree)}| = \sum_{c=1}^{|C|} (|V_c| - 1) = \sum_{c=1}^{|C|} |V_c| - \sum_{c=1}^{|C|} 1 = |V| - |C|$$

and

$$|E^{(back)}| = |E| - |E^{(tree)}| = |E| - (|V| - |C|) = |E| - |V| + |C|,$$

where $|E_c^{(tree)}|$ and $|V_c|$ are the numbers of tree edges and vertices in the cth connected component, respectively.

4.

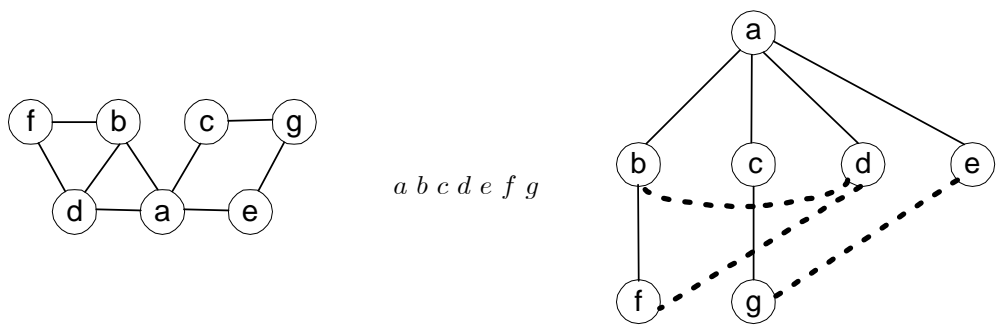

Here is the result of the BFS traversal of the graph of Problem 1:

(i) (ii) (iii)

(i) the graph; (ii) the traversal's queue; (iii) the tree (the tree and cross edges are shown with solid and dotted lines, respectively).

5. We'll prove the assertion in question by contradiction. Assume that a BFS tree of some undirected graph has a cross edge connecting two vertices u and v such that $level[u] \geq level[v] + 2$. But $level[u] = d[u]$ and $level[v] = d[v]$, where $d[u]$ and $d[v]$ are the lengths of the minimum-edge paths from the root to vertices u and v, respectively. Hence, we have $d[u] \geq d[v] + 2$. The last inequality contradicts the fact that $d[u]$ is the length of the minimum-edge path from the root to vertex u because the minimum-edge path of length $d[v]$ from the root to vertex v followed by edge (v, u) has fewer edges than $d[u]$.

6. a. A graph has a cycle if and only if its BFS forest has a cross edge.

   b.

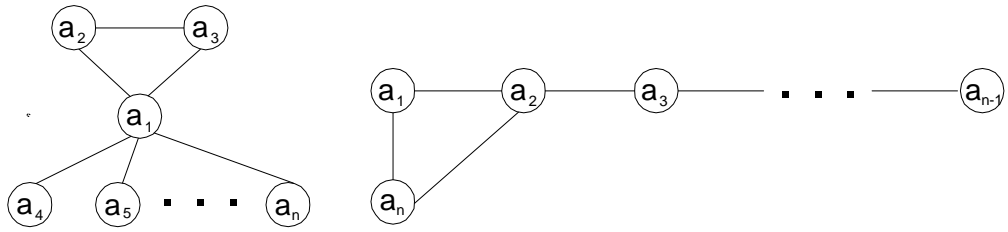

Both traversals, DFS and BFS, can be used for checking a graph's acyclicity. For some graphs, a DFS traversal discovers a back edge in its DFS forest sooner than a BFS traversal discovers a cross edge (see example (i) below); for others the exactly opposite is the case (see example (ii) below).

(i) (ii)

7. Start a DFS (or BFS) traversal at an arbitrary vertex and mark the visited vertices with 1. By the time the traversal's stack (queue) becomes empty, all the vertices in the same connected component as the starting vertex, and only they, will have been marked with 1. If there are unvisited vertices left, restart the traversal at one of them and mark all the vertices being visited with 2, and so on until no unvisited vertices are left.

8. a. Let F be a DFS forest of a graph. It is not difficult to see that F is 2-colorable if and only if there is no back edge connecting two vertices both on odd levels or both on even levels. It is this property that a DFS traversal needs to verify. Note that a DFS traversal can mark vertices as even or odd when it reaches them for the first time.

   b. Similarly to part (a), a graph is 2-colorable if and only if its BFS forest has no cross edge connecting vertices on the same level. Use a BFS traversal to check whether or not such a cross edge exists.

9. n/a

10. a.

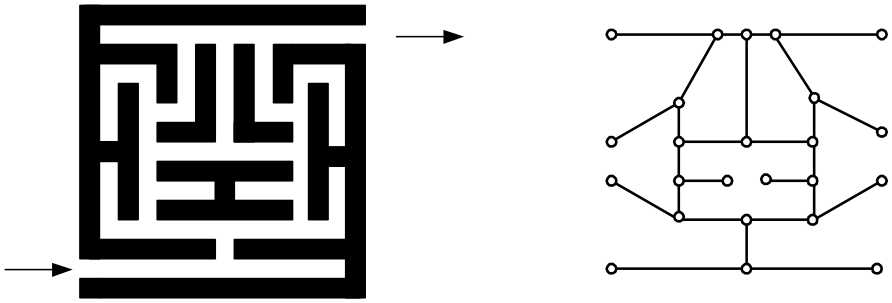

Here is the maze and a graph representing it:

b. DFS is much more convenient for going through a maze than BFS. When DFS moves to a next vertex, it is connected to a current vertex by an edge (i.e., "close nearby" in the physical maze), which is not generally the case for BFS. In fact, DFS can be considered a generalization of an ancient right-hand rule for maze traversal: go through the maze in such a way so that your right hand is always touching a wall.

11. The sequence shown in the figure below solves the puzzle in six steps, which is the minimum.

Step#	8-pint jug	5-pint jug	3-pint jug
	8	0	0
1	3	5	0
2	3	2	3
3	6	2	0
4	6	0	2
5	1	5	2
6	1	4	3

Solution to the Three Jugs puzzle

Although the solution can be obtained by trial and error, there is a systematic way of getting to it. We can represent a state of the jars by a triple of nonnegative integers indicating the amount of water in the 3-pint, 5-pint, and 8-pint jugs, respectively. Thus, we start with the triple 008. We will consider all legal transformations from a current state of the jugs to new possible states in the BFS manner. We initialize the queue with the initial state triple 008 and repeat the following until a desired state—a triple containing a 4—is encountered for the first time. For the state at the front of the queue, label all the *new*

states reachable from it by the triple of the front state, add them to the queue, and then delete the front state from the queue. After a desired state is reached for the first time, follow the labels backwards to get the shortest sequence of transformations that solve the puzzle.

The application of this algorithm to the puzzle's data yields the following sequence of the queue states, where the aforementioned labels are shown as subscripts the first time the new triples are added to the queue:

$$008 \mid 305_{008}, 053_{008} \mid 053,\ 035_{305}, 350_{305} \mid 035,\ 350,\ 323_{053} \mid 350,\ 323,\ 332_{035} \mid 323,\ 332 \mid$$
$$332,\ 026_{323} \mid 026,\ 152_{332} \mid 152,\ 206_{026} \mid 206,\ 107_{152} \mid 107,\ 251_{206} \mid 251,\ 017_{107} \mid 017,\ 341_{251}$$

Tracing the labels from that of 341 backwards, we get the following transformation sequence that solves the puzzle in the minimum number of six steps:

$$008 \to 053 \to 323 \to 026 \to 206 \to 251 \to 341.$$

This file contains the exercises, hints, and solutions for Chapter 4 of the book "Introduction to the Design and Analysis of Algorithms," 3d edition, by A. Levitin. The problems that might be challenging for at least some students are marked by $\triangleright$; those that might be difficult for a majority of students are marked by $\blacktriangleright$.

Exercises 4.1

1. *Ferrying soldiers* A detachment of n soldiers must cross a wide and deep river with no bridge in sight. They notice two 12-year-old boys playing in a rowboat by the shore. The boat is so tiny, however, that it can only hold two boys or one soldier. How can the soldiers get across the river and leave the boys in joint possession of the boat? How many times need the boat pass from shore to shore?

2.

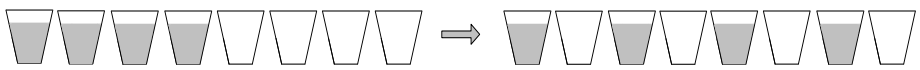

Alternating glasses a. There are $2n$ glasses standing next to each other in a row, the first n of them filled with a soda drink while the remaining n glasses are empty. Make the glasses alternate in a filled-empty-filled-empty pattern in the minimum number of glass moves.

   b. Solve the same problem if $2n$ glasses—n with a drink and n empty—are initially in a random order.

3. *Marking cells* Design an algorithm for the following task. For any even n, mark n cells on an infinite sheet of graph paper so that each marked cell has an odd number of marked neighbors. Two cells are considered neighbors if they are next to each other either horizontally or vertically but not diagonally. The marked cells must form a contiguous region, that is a region in which there is a path between any pair of marked cell that goes through a sequence of marked neighbors. [Kor05]

4. Design a decrease-by-one algorithm for generating the power set of a set of n elements. (The power set of a set S is the set of all the subsets of S, including the empty set and S itself.)

5. Consider the following algorithm to check connectivity of a graph defined by its adjacency matrix.

   Algorithm *Connected*$(A[0..n-1, 0..n-1])$

//Input: Adjacency matrix $A[0..n-1, 0..n-1])$ of an undirected graph G
//Output: 1 (true) if G is connected and 0 (false) if it is not
if $n = 1$ **return** 1 //one-vertex graph is connected by definition
else
    if **not** *Connected*$(A[0..n-2, 0..n-2])$ **return** 0

```
else for j ← 0 to n − 2 do
        if A[n − 1, j] return 1
    return 0
```

Does this algorithm work correctly for every undirected graph with $n > 0$ vertices? If you answer "yes," indicate the algorithm's efficiency class in the worst case; if you answer "no," explain why.

6. *Team ordering* You have results of a completed round-robin tournament in which n teams played each other once. Each game ended either with a victory of one the teams or with a tie. Design an algorithm that lists the teams in a sequence so that every team did not loose the game with the team listed immediately after it. What is the time efficeincy class of your algorithm?

7. Apply insertion sort to sort the list E, X, A, M, P, L, E in alphabetical order.

8. a. What sentinel should be put before the first element of an array being sorted in order to avoid checking the in-bound condition $j \geq 0$ on each iteration of the inner loop of insertion sort?

   b. Will the version with the sentinel be in the same efficiency class as the original version?

9. Is it possible to implement insertion sort for sorting linked lists? Will it have the same $O(n^2)$ efficiency as the array version?

10. Consider the following version of insertion sort.

```
Algorithm InsertSort2(A[0..n − 1])
for i ← 1 to n − 1 do
    j ← i − 1
    while j ≥ 0 and A[j] > A[j + 1] do
        swap(A[j], A[j + 1])
        j ← j − 1
```

    What is its time efficiency? How is it compared to that of the version given in the text?

11. Let $A[0..n-1]$ be an array of n sortable elements. (For simplicity, you can assume that all the elements are distinct.) Recall that a pair of its elements $(A[i], A[j])$ is called an ***inversion*** if $i < j$ and $A[i] > A[j]$.

    a. What arrays of size n have the largest number of inversions and what is this number? Answer the same questions for the smallest number of inversions.

b.▶ Show that the average-case number of key comparisons in insertion sort is given by the formula

$$C_{avg}(n) \approx \frac{n^2}{4}.$$

12. Shellsort (more accurately Shell's sort) is an important sorting algorithm which works by applying insertion sort to each of several interleaving sublists of a given list. On each pass through the list, the sublists in question are formed by stepping through the list with an increment h_i taken from some predefined decreasing sequence of step sizes, $h_1 > ... > h_i > ... > 1$, which must end with 1. (The algorithm works for any such sequence, though some sequences are known to yield a better efficiency than others. For example, the sequence 1, 4, 13, 40, 121, ... , used, of course, in reverse, is known to be among the best for this purpose.)

    a. Apply shellsort to the list

    $$S,\ H,\ E,\ L,\ L,\ S,\ O,\ R,\ T,\ I,\ S,\ U,\ S,\ E,\ F,\ U,\ L$$

    b. Is shellsort a stable sorting algorithm?

Hints to Exercises 4.1

1. Solve the problem for $n = 1$.

2. You may consider pouring soda from a filled glass into an empty glass as one move.

3. It's easier to use the bottom-up approach.

4. Use the fact that all the subsets of an n-element set $S = \{a_1, ..., a_n\}$ can be divided into two groups: those that contain a_n and those that do not.

5. The answer is "no."

6. Use the same idea that underlies insertion sort.

7. Trace the algorithm as we did in the text for another input (see Fig. 4.4).

8. a. The sentinel should stop the smallest element from moving beyond the first position in the array.

   b. Repeat the analysis performed in the text for the sentinel version.

9. Recall that we can access elements of a singly linked list only sequentially.

10. Since the only difference between the two versions of the algorithm is in the inner loop's operations, you should estimate the difference in the running times of one repetition of this loop.

11. a. Answering the questions for an array of three elements should lead to the general answers.

    b. Assume for simplicity that all elements are distinct and that inserting $A[i]$ in each of the $i + 1$ possible positions among its predecessors is equally likely. Analyze the sentinel version of the algorithm first.

12. a. Note that it is more convenient to sort sublists in parallel, i.e., compare $A[0]$ with $A[h_i]$, then $A[1]$ with $A[1 + h_i]$, and so on.

    b. Recall that, generally speaking, sorting algorithms that can exchange elements far apart are not stable.

Solutions to Exercises 4.1

1. First, the two boys take the boat to the other side, after which one of them returns with the boat. Then a soldier takes the boat to the other side and stays there while the other boy returns the boat. These four trips reduce the problem's instance of size n (measured by the number of soldiers to be ferried) to the instance of size $n-1$. Thus, if this four-trip procedure is repeated the total of n times, the problem will be solved after the total of $4n$ trips.

2. a. Assuming that the glasses are numbered left to right from 1 to $2n$, pour soda from glass 2 into glass $2n-1$. This makes the first and last pair of glasses alternate in the required pattern and hence reduces the problem to the same problem with $2(n-2)$ middle glasses. If n is even, the number of times this operation needs to be repeated is equal to $n/2$; if n is odd, it is equal to $(n-1)/2$. The formula $\lfloor n/2 \rfloor$ provides a closed-form answer for both cases. Note that this can also be obtained by solving the recurrence $M(n) = M(n-2) + 1$ for $n > 2$, $M(2) = 1$, $M(1) = 0$, where $M(n)$ is the number of moves made by the decrease-by-two algorithm described above. Since any algorithm for this problem must move at least one filled glass for each of the $\lfloor n/2 \rfloor$ nonoverlapping pairs of the filled glasses, $\lfloor n/2 \rfloor$ is the least number of moves needed to solve the problem.

   For an alternative algorithm, see a more general version of the problem in part (b).

   Note: The problem was discussed in Martin Gardner's *aha!Insight*, Scientific American/W.H.Freeman, p. 7.

   b. In the final state of the glasses, all the glasses in the odd positions have to be filled and all the glasses in the even positions must be empty. If in the initial state of the puzzle there are k $(0 \le k \le n)$ full glasses in even positions, there are also k empty glasses in odd positions. To solve the puzzle in the minimum number of moves, it's necessary and sufficient to pour soda from the k glasses in the even positions into the k empty glasses in the odd positions. To find needed pairs of such glasses, one can simply scan the row of the glasses to find the next full glass in an even position and the next empty glass in an odd position.

3.

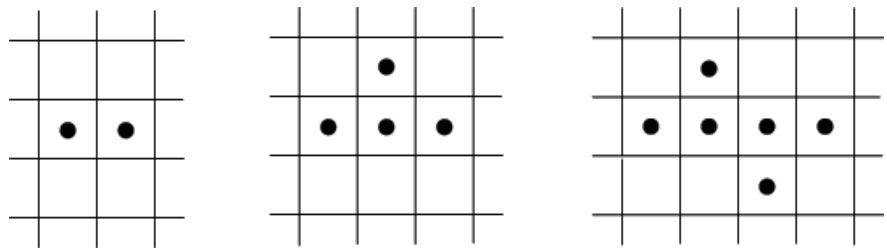

For $n = 2$, an obvious solution is depicted in the figure below (the first figure) . Marking two cells adjacent to, say, the rightmost cell in this solution—one horizontally and the other vertically (say, up)—yields a solution for $n = 4$ (the middle figure). Repeating the same operation again but marking the vertical neighbor below rather than above the rightmost

cell, yields a solution for $n = 6$ (the right figure). In this manner, we can solve the puzzle for any even value of n.

Solutions to the *Marking Cells* puzzle for $n = 2$, $n = 4$, and $n = 6$

Note: The problem is from B. A. Kordemsky's *Mathematical Charmers*, Oniks, 2005 (in Russian).

4. Here is a general outline of a recursive algorithm that create list $L(n)$ of all the subsets of $\{a_1, ..., a_n\}$ (see a more detailed discussion in Section 4.3):

   if $n = 0$ **return** list $L(0)$ containing the empty set as its only element
   else create recursively list $L(n-1)$ of all the subsets of $\{a_1, ..., a_{n-1}\}$
   append a_n to each element of $L(n-1)$ to get list T
   return $L(n)$ obtained by concatenation of $L(n-1)$ and T

5. The line if **not** *Connected*$(A[0..n-2, 0..n-2])$ **return** 0 is incorrect. As a counter-example, consider a graph in which the first $n-1$ points have no edges between them but each has an edge connecting it to the nth vertex.

6. Initialize the desired list with any of the teams. For each of the other teams, scan the list to insert it before the first team it didn't loose or at the list's end if it lost to all the teams currently on the list. The efficeincy of the algorithm is $O(n^2)$, because in the worst case each of the teams will be inserted in the end of the list after checking $1+2+...+(n-1) = (n-1)n/2$ teams already on the list.

7. Sorting the list E,X,A, M, P, L, E in alphabetical order with insertion sort:

E	X	A	M	P	L	E
E |	**X**					
E	X |	**A**				
A	E	X |	**M**			
A	E	M	X |	**P**		
A	E	M	P	X |	**L**	
A	E	L	M	P	X |	**E**
A	E	E	L	M	P	X

8. a. -∞ or, more generally, any value less than or equal to every element in the array.

   b. Yes, the efficiency class will stay the same. The number of key comparisons for strictly decreasing arrays (the worst-case input) will be

$$C_{worst}(n) = \sum_{i=1}^{n-1} \sum_{j=-1}^{i-1} 1 = \sum_{i=1}^{n-1} (i+1) = \sum_{i=1}^{n-1} i + \sum_{i=1}^{n-1} 1 = \frac{(n-1)n}{2} + (n-1) \in \Theta(n^2).$$

9. Yes, but we will have to scan the sorted part left to right while inserting $A[i]$ to get the same $O(n^2)$ efficiency as the array version.

10. The efficiency classes of both versions will be the same. The inner loop of *InsertionSort* consists of one key assignment and one index decrement; the inner loop of *InsertionSort2* consists of one key swap (i.e., three key assignments) and one index decrement. If we disregard the time spent on the index decrements, the ratio of the running times should be estimated as $3c_a/c_a = 3$; if we take into account the time spent on the index decrements, the ratio's estimate becomes $(3c_a + c_d)/(c_a + c_d)$,where c_a and c_d are the times of one key assignment and one index decrement, respectively.

11. a. The largest number of inversions for $A[i]$ $(0 \le i \le n-1)$ is $n-1-i$; this happens if $A[i]$ is greater than all the elements to the right of it. Therefore, the largest number of inversions for an entire array happens for a strictly decreasing array. This largest number is given by the sum:

$$\sum_{i=0}^{n-1} (n-1-i) = (n-1) + (n-2) + \cdots + 1 + 0 = \frac{(n-1)n}{2}.$$

   The smallest number of inversions for $A[i]$ $(0 \le i \le n-1)$ is 0; this happens if $A[i]$ is smaller than or equal to all the elements to the right of it. Therefore, the smallest number of inversions for an entire array will be 0 for nondecreasing arrays.

   b. Assuming that all elements are distinct and that inserting $A[i]$ in each of the $i+1$ possible positions among its predecessors is equally likely, we obtain the following for the expected number of key comparisons on the ith iteration of the algorithm's sentinel version:

$$\frac{1}{i+1} \sum_{j=1}^{i+1} j = \frac{1}{i+1} \frac{(i+1)(i+2)}{2} = \frac{i+2}{2}.$$

   Hence for the average number of key comparisons, $C_{avg}(n)$,we have

$$C_{avg}(n) = \sum_{i=1}^{n-1} \frac{i+2}{2} = \frac{1}{2} \sum_{i=1}^{n-1} i + \sum_{i=1}^{n-1} 1 = \frac{1}{2} \frac{(n-1)n}{2} + n - 1 \approx \frac{n^2}{4}.$$

For the no-sentinel version, the number of key comparisons to insert $A[i]$ before and after $A[0]$ will be the same. Therefore the expected number of key comparisons on the ith iteration of the no-sentinel version is:

$$\frac{1}{i+1}\sum_{j=1}^{i} j + \frac{i}{i+1} = \frac{1}{i+1}\frac{i(i+1)}{2} + \frac{i}{i+1} = \frac{i}{2} + \frac{i}{i+1}.$$

Hence, for the average number of key comparisons, $C_{avg}(n)$,we have

$$C_{avg}(n) = \sum_{i=1}^{n-1}(\frac{i}{2} + \frac{i}{i+1}) = \frac{1}{2}\sum_{i=1}^{n-1} i + \sum_{i=1}^{n-1}\frac{i}{i+1}.$$

We have a closed-form formula for the first sum:

$$\frac{1}{2}\sum_{i=1}^{n-1} i = \frac{1}{2}\frac{(n-1)n}{2} = \frac{n^2-n}{4}.$$

The second sum can be estimated as follows:

$$\sum_{i=1}^{n-1}\frac{i}{i+1} = \sum_{i=1}^{n-1}(1-\frac{1}{i+1}) = \sum_{i=1}^{n-1} 1 - \sum_{i=1}^{n-1}\frac{1}{i+1} = n-1-\sum_{j=2}^{n} j = n - H_n,$$

where $H_n = \sum_{j=1}^{n} 1/j \approx \ln n$ according to a well-known formula quoted in Appendix A. Hence, for the no-sentinel version of insertion sort too, we have

$$C_{avg}(n) \approx \frac{n^2-n}{4} + n - H_n \approx \frac{n^2}{4}.$$

12. a. Applying shellsort to the list S_1,H,E_1,L_1,L_2,S_2,O,R,T,I,S_3,U_1,S_4,E_2,F,U_2,L_3 with the step-sizes 13, 4, and 1 yields the following. (If a comparison causes

a swap, only the swap's result is shown.)

0	1	2	3	4	5	6	7	8	9	10	11	12	13	14	15	16
S_1	H	E_1	L_1	L_2	S_2	O	R	T	I	S_3	U_1	S_4	E_2	F	U_2	L_3
E_2													S_1			
	F													H		
		E_1													U_2	
			L_1													L_3
E_2				L_2												
	F				S_2											
		E_1				O										
			L_1				R									
				L_2				T								
					I				S_2							
	F				I											
						O				S_3						
							R				U_1					
								S_4				T				
				L_2				S_4								
									S_2				S_1			
										H				S_3		
						H				O						
		E_1				H										
											U_1				U_2	
												L_3				T
								L_3				S_4				
				L_2				L_3								
E_2	F	E_1	L_1	L_2	I	H	R	L_3	S_2	O	U_1	S_4	S_1	S_3	U_2	T

The final pass with the step-size 1—sorting the last array by insertion sort—is omitted from the solution because of its simplicity. Note that since relatively few elements in the last array are out of order as a result of the work done on the preceding passes of shellsort, insertion sort will need significantly fewer comparisons to finish the job than it would have needed if it were applied to the initial array.

b. Shellsort is not stable. As a counterexample for shellsort with the sequence of step-sizes 4 and 1, consider, say, the array 5, 1, 2, 3, 1. The first pass with the step-size of 4 will exchange 5 with the last 1, changing the relative ordering of the two 1's in the array. The second pass with the step-size of 1, which is insertion sort, will not make any exchanges because the array is already sorted.

Exercises 4.2

1. Apply the DFS-based algorithm to solve the topological sorting problem for the following digraphs:

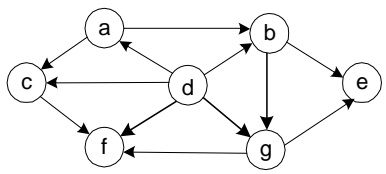

(a)

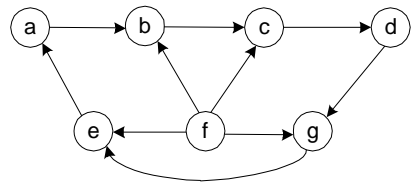

(b)

.

2. a. Prove that the topological sorting problem has a solution for a digraph if and only if it is a dag.

   b. For a digraph with n vertices, what is the largest number of distinct solutions the topological sorting problem can have?

3. a. What is the time efficiency of the DFS-based algorithm for topological sorting?

   b. How can one modify the DFS-based algorithm to avoid reversing the vertex ordering generated by DFS?

4. Can one use the order in which vertices are pushed onto the DFS stack (instead of the order they are popped off it) to solve the topological sorting problem?

5. Apply the source-removal algorithm to the digraphs of Problem 1.

6. a. Prove that a dag must have at least one source.

   b. How would you find a source (or determine that such a vertex does not exist) in a digraph represented by its adjacency matrix? What is the time efficiency of this operation?

   c. How would you find a source (or determine that such a vertex does not exist) in a digraph represented by its adjacency lists? What is the time efficiency of this operation?

7. $\triangleright$ Can you implement the source-removal algorithm for a digraph represented by its adjacency lists so that its running time is in $O(|V| + |E|)$?

8. Implement the two topological sorting algorithms in the language of your choice. Run an experiment to compare their running times.

9. A digraph is called ***strongly connected*** if for any pair of two distinct vertices u and v, there exists a directed path from u to v and a directed path

from v to u. In general, a digraph's vertices can be partitioned into disjoint maximal subsets of vertices that are mutually accessible via directed paths of the digraph; these subsets are called ***strongly connected components***. There are two DFS-based algorithms for identifying strongly connected components. Here is the simpler (but somewhat less efficient) one of the two:

Step 1 Do a DFS traversal of the digraph given and number its vertices in the order that they become dead ends.

Step 2 Reverse the directions of all the edges of the digraph.

Step 3 Do a DFS traversal of the new digraph by starting (and, if necessary, restarting) the traversal at the highest numbered vertex among still unvisited vertices.

The strongly connected components are exactly the subsets of vertices in each DFS tree obtained during the last traversal.

a.

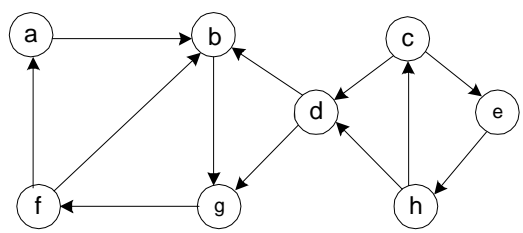

Apply this algorithm to the following digraph to determine its strongly connected components.

b. What is the time efficiency class of this algorithm? Give separate answers for the adjacency matrix representation and adjacency list representation of an input graph.

c. How many strongly connected components does a dag have?

10.

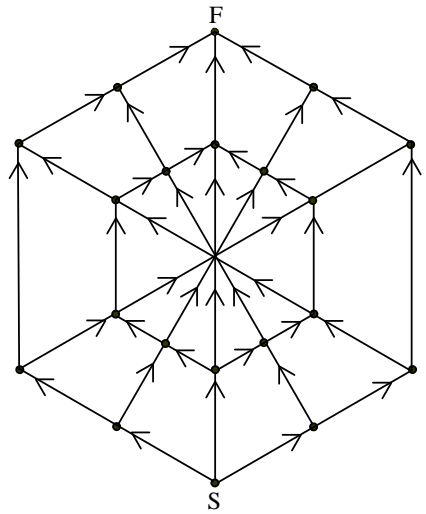

Spiders's web A spider sits at the bottom (point S) of its web, while a fly sits at the top (F). How many different ways can the spider reach the fly by moving along the web's lines in the directions indicated by the arrows?

[Kor05]

Hints to Exercises 4.2

1. Trace the algorithm as it is done in the text for another digraph (see Fig. 4.7).

2. a. You need to prove two assertions: (i) if a digraph has a directed cycle, then the topological sorting problem does not have a solution; (ii) if a digraph has no directed cycles, the problem has a solution.

   b. Consider an extreme type of a digraph.

3. a. How does it relate to the time efficiency of DFS?

   b. Do you know the length of the list to be generated by the algorithm? Where should you put, say, the first vertex being popped off a DFS traversal stack for the vertex to be in its final position?

4. Try to do this for a small example or two.

5. Trace the algorithm on the instances given as it is done in the section (see Fig. 4.8).

6. a. Use a proof by contradiction.

   b. If you have difficulty answering the question, consider an example of a digraph with a vertex with no incoming edges and write down its adjacency matrix.

   c. The answer follows from the definitions of the source and adjacency lists.

7. For each vertex, store the number of edges entering the vertex in the remaining subgraph. Maintain a queue of the source vertices.

9. a. Trace the algorithm on the input given by following the steps of the algorithm as indicated.

   b. Determine the efficiency for each of the three principal steps of the algorithm and then determine the overall efficiency. Of course, the answers depend on whether a digraph is represented by its adjacency matrix or by its adjacency lists.

10. Take advantage of topological sorting and the graph's symmetry.

Solutions to Exercises 4.2

1. a.

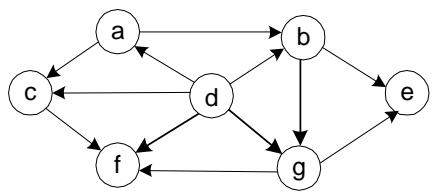

The digraph and the stack of its DFS traversal that starts at vertex a are given below:

	f		
e	g		
b		c	
a			d

The vertices are popped off the stack in the following order:

$$e\ f\ g\ b\ c\ a\ d.$$

The topological sorting order obtained by reversing the list above is

$$d\ a\ c\ b\ g\ f\ e.$$

b.

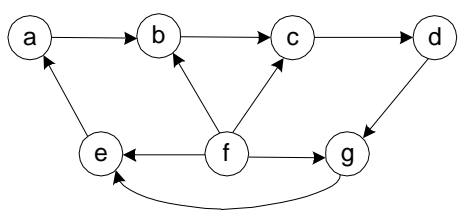

The digraph below is not a dag. Its DFS traversal that starts at a encounters a back edge from e to a:

e
g
d
c
b
a

2. a. Let us prove by contradiction that if a digraph has a directed cycle, then the topological sorting problem does not have a solution. Assume that $v_{i_1}, ..., v_{i_n}$ is a solution to the topological sorting problem for a digraph with a directed cycle. Let v_{i_k} be the leftmost vertex of this cycle on the list $v_{i_1}, ..., v_{i_n}$. Since the cycle's edge entering v_{i_k} goes right to left, we have a contradiction that proves the assertion.

If a digraph has no directed cycles, a solution to the topological sorting problem is fetched by either of the two algorithms discussed in the section. (The correctness of the DFS-based algorithm was explained there; the correctness of the source removal algorithm stems from the assertion of Problem 6a.)

b. For a digraph with n vertices and no edges, any permutation of its

vertices solves the topological sorting problem. Hence, the answer to the question is $n!$.

3. a. Since reversing the order in which vertices have been popped off the DFS traversal stack is in $\Theta(|V|)$, the running time of the algorithm will be the same as that of DFS (except for the fact that it can stop before processing the entire digraph if a back edge is encountered). Hence, the running time of the DFS-based algorithm is in $O(|V|^2)$ for the adjacency matrix representation and in $O(|V|+|E|)$ for the adjacency lists representation.

   b. Fill the array of length $|V|$ with vertices being popped off the DFS traversal stack right to left.

4.

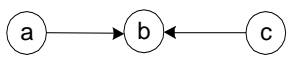

The answer is no. Here is a simple counterexample:

   The DFS traversal that starts at a pushes the vertices on the stack in the order a, b, c, and neither this ordering nor its reversal solves the topological sorting problem correctly.

5. a.

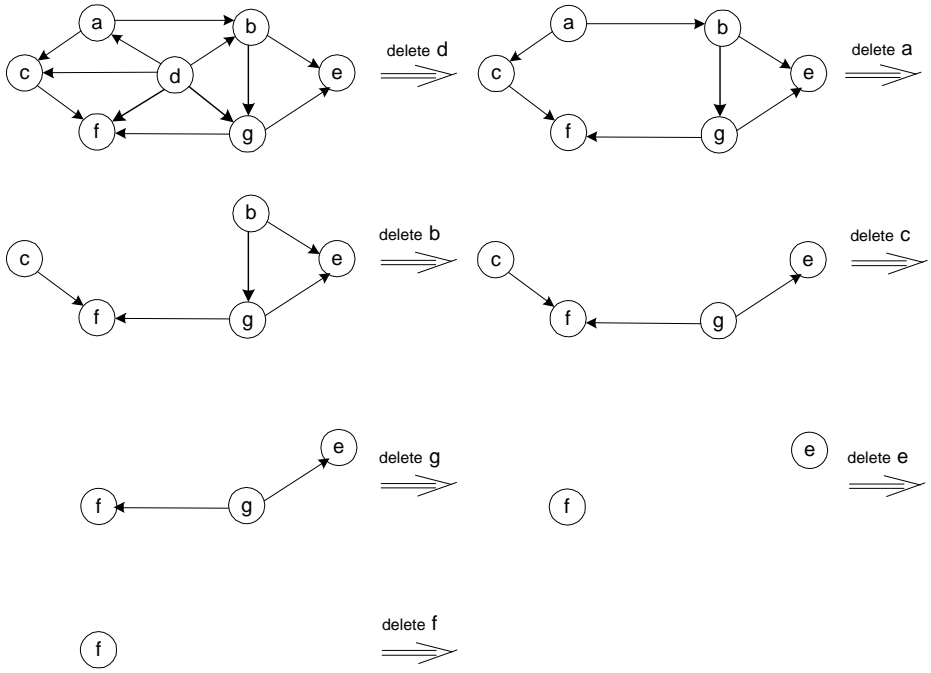

The topological ordering obtained is $d \quad a \quad b \quad c \quad g \quad e \quad f$.

b.

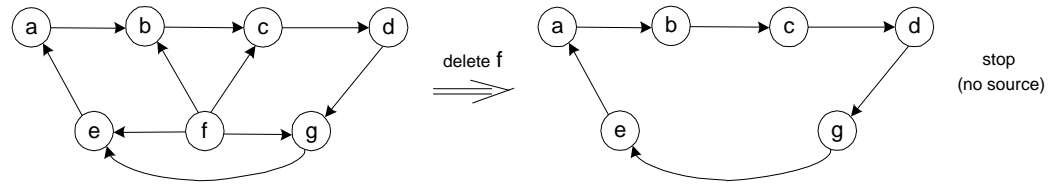

The topological sorting is impossible.

6. a. Assume that, on the contrary, there exists a dag with every vertex having an incoming edge. Reversing all its edges would yield a dag with every vertex having an outgoing edge. Then, starting at an arbitrary vertex and following a chain of such outgoing edges, we would get a directed cycle no later than after $|V|$ steps. This contradiction proves the assertion.

   b. A vertex of a dag is a source if and only if its column in the adjacency matrix contains only 0's. Looking for such a column is a $O(|V|^2)$ operation.

   c. A vertex of a dag is a source if and only if this vertex appears in none of the dag's adjacency lists. Looking for such a vertex is a $O(|V| + |E|)$ operation.

7. The answer to this well-known problem is yes (see, e.g., [KnuI], pp. 264-265).

8. n/a

9. a.

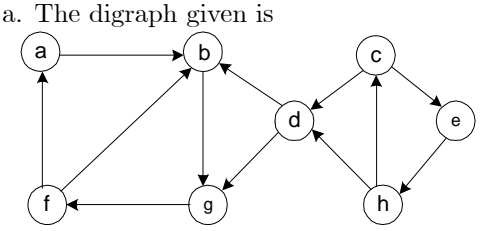

The digraph given is

The stack of the first DFS traversal, with a as its starting vertex, will look as follows:

f_1		
g_2		h_6
b_3	d_5	e_7
a_4	c_8	

(The numbers indicate the order in which the vertices are popped off the stack.)

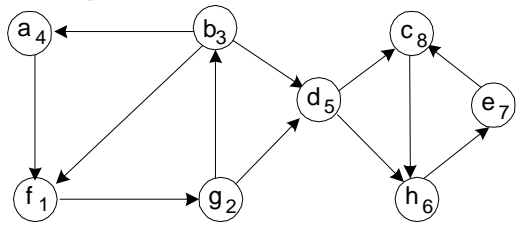

The digraph with the reversed edges is

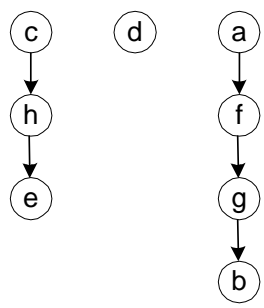

The stack and the DFS trees (with only tree edges shown) of the DFS traversal of the second digraph will be as follows:

		b
e		g
h		f
c	d	a

The strongly connected components of the given digraph are:

$$\{c, h, e\}, \quad \{d\}, \quad \{a, f, g, b\}.$$

b. If a graph is represented by its adjacency matrix, then the efficiency of the first DFS traversal will be in $\Theta(|V|^2)$. The efficiency of the edge-reversal step (set $B[j, i]$ to 1 in the adjacency matrix of the new digraph if $A[i, j] = 1$ in the adjacency matrix of the given digraph and to 0 otherwise) will also be in $\Theta(|V|^2)$. The time efficiency of the last DFS traversal of the new graph will be in $\Theta(|V|^2)$, too. Hence, the efficiency of the entire algorithm will be in $\Theta(|V|^2) + \Theta(|V|^2) + \Theta(|V|^2) = \Theta(|V|^2)$.

The answer for a graph represented by its adjacency lists will be, by similar reasoning (with a necessary adjustment for the middle step), in $\Theta(|V| + |E|)$.

10.

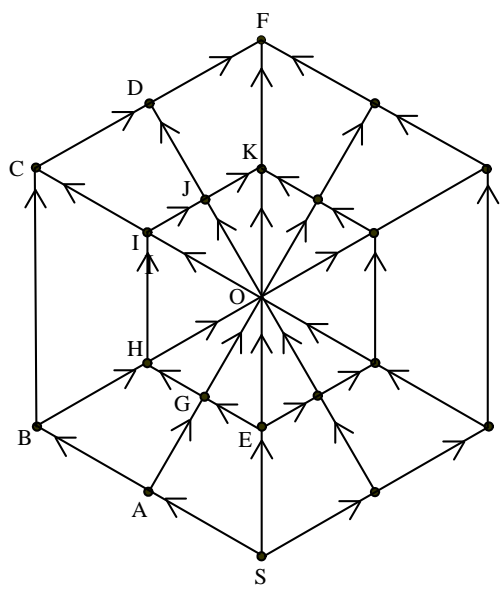

The total number of directed paths from S to a vertex v of the spider's digraph can be obtained as the sum of the directed paths from S to all the vertices u for which there is a directed edge from u to v. Because of the digraph's symmetry with respect to the "straight" four-edge path from S to F, for each of the verices on this path including F, the sum of the paths can be simplified by doubling the number of paths entering the vertex from the left and disregarding the paths entering the vertex from the right. To be able to compute the path sums, we need to topologically sort the left part of the digraph; a result of this linear ordering is shown in the list below. Then the sums can be computed by processing the vertices in this linear order, doubling the countribution for every edge entering the vertex in question from the left. These numbers are shown in the list given.

S(1)–A(1)–B(1)–E(1)–G(1)–H(3)–O(11)–I(14)–C(15)–J(25)–D(40)–K(61)–F(141).

Thus, there are 141 paths from S to F.

Exercises 4.3

1. Is it realistic to implement an algorithm that requires generating all permutations of a 25-element set on your computer? What about all the subsets of such a set?

2. Generate all permutations of $\{1, 2, 3, 4\}$ by

   a. the bottom-up minimal-change algorithm.

   b. the Johnson-Trotter algorithm.

   c. the lexicographic–order algorithm.

3. Write a program for generating permutations in lexicographic order.

4. ▶ Consider a simple implementation of the following algorithm for generating permutations discovered by B. Heap [Hea63].

```
Algorithm HeapPermute(n)
//Implements Heap's algorithm for generating permutations
//Input: A positive integer n and a global array A[1..n]
//Output: All permutations of elements of A
if n = 1
    write A
else
    for i ← 1 to n do
        HeapPermute(n − 1)
        if n is odd
            swap A[1] and A[n]
        else swap A[i] and A[n]
```

   a. Trace the algorithm by hand for $n = 2$, 3, and 4.

   b. Prove the correctness of Heap's algorithm.

   c. What is the time efficiency of this algorithm?

5. Generate all the subsets of a four-element set $A = \{a_1, a_2, a_3, a_4\}$ by each of the two algorithms outlined in this section.

6. What simple trick would make the bit string–based algorithm generate subsets in squashed order?

7. Write pseudocode for a recursive algorithm for generating all 2^n bit strings of length n.

8. Write a nonrecursive algorithm for generating 2^n bit strings of length n that implements bit strings as arrays and does not use binary additions.

9. a. Generate the binary reflexive Gray code of order 4.

   b. Trace the following nonrecursive algorithm to generate the binary reflexive Gray code of order 4. Start with the n-bit string of all 0's. For $i = 1, 2, ..., 2^{n-1}$, generate the ith bit string by flipping bit b in the previous bit string, where b is the position of the least significant 1 in the binary representation of i.

10. ► Design a decrease-and-conquer algorithm for generating all combinations of k items chosen from n, i.e., all k-element subsets of a given n-element set. Is your algorithm a minimal-change algorithm?

11. *Gray code and the Tower of Hanoi*

    (a) ▷ Show that the disk moves made in the classic recursive algorithm for the Tower-of-Hanoi puzzle can be used for generating the binary reflected Gray code.

    (b) ► Show how the binary reflected Gray code can be used for solving the Tower-of-Hanoi puzzle.

12. *Fair attraction* In olden days, one could encounter the following attraction at a fair. A light bulb was connected to several switches in such a way that it lighted up only when all the switches were closed. Each switch was controlled by a push button; pressing the button toggled the switch, but there was no way to know the state of the switch. The object was to turn the light bulb on. Design an algorithm to turn on the light bulb with the minimum number of button pushes needed in the worst case for n switches.

Hints to Exercises 4.3

1. Use standard formulas for the numbers of these combinatorial objects. For the sake of simplicity, you may assume that generating one combinatorial object takes the same time as, say, one assignment.

2. We traced the algorithms on smaller instances in the section.

3. See an outline of this algorithm in the section.

4. a. Trace the algorithm for $n = 2$; take advantage of this trace in tracing the algorithm for $n = 3$ and then use the latter for $n = 4$.

   b. Show that the algorithm generates $n!$ permutations and that all of them are distinct. Use mathematical induction.

   c. Set up a recurrence relation for the number of swaps made by the algorithm. Find its solution and the solution's order of growth. You may need the formula: $e \approx \sum_{i=0}^{n} \frac{1}{i!}$ for large values of n.

5. We traced both algorithms on smaller instances in the section.

6. Tricks become boring after they have been given away.

7. This is not a difficult exercise because of the obvious way of getting bit strings of length n from bit strings of length $n - 1$.

8. You may still mimic the binary addition without using it explicitly.

9. Just trace the algorithms for $n = 4$.

10. There are several decrease-and–conquer algorithms for this problem. They are more subtle than one might expect. Generating combinations in a predefined order (increasing, decreasing, lexicographic) helps with both a design and a correctness proof. The following simple property is very helpful. Assuming with no loss of generality that the underlying set is $\{1, 2, ..., n\}$, there are $\binom{n-i}{k-1}$ k-subsets whose smallest element is i, $i = 1, 2, ..., n-k+1$.

11. Represent the disk movements by flipping bits in a binary n-tuple.

12. Thinking about the switches as bits of a bit string could be helpful but not necessary.

Solutions to Exercises 4.3

1. Since $25! \approx 1.5 \cdot 10^{25}$, it would take an unrealistically long time to generate this number of permutations even on a supercomputer. On the other hand, $2^{25} \approx 3.3 \cdot 10^7$, which would take about 0.3 seconds to generate on a computer making one hundred million operations per second.

2. a. The permutations of $\{1, 2, 3, 4\}$ generated by the bottom-up minimal-change algorithm:

start	1			
insert 2 into 1 right to left	12	21		
insert 3 into 12 right to left	123	132	312	
insert 3 into 21 left to right	321	231	213	
insert 4 into 123 right to left	1234	1243	1423	4123
insert 4 into 132 left to right	4132	1432	1342	1324
insert 4 into 312 right to left	3124	3142	3412	4312
insert 4 into 321 left to right	4321	3421	3241	3214
insert 4 into 231 right to left	2314	2341	2431	4231
insert 4 into 213 left to right	4213	2413	2143	2134

b. The permutations of $\{1, 2, 3, 4\}$ generated by the Johnson-Trotter algorithm. (Read horizontally; the largest mobile element is shown in bold.)

$\overleftarrow{1}\,\overleftarrow{2}\,\overleftarrow{3}\,\overleftarrow{\mathbf{4}}$	$\overleftarrow{1}\,\overleftarrow{2}\,\overleftarrow{\mathbf{4}}\,\overleftarrow{3}$	$\overleftarrow{1}\,\overleftarrow{\mathbf{4}}\,\overleftarrow{2}\,\overleftarrow{3}$	$\overleftarrow{4}\,\overleftarrow{1}\,\overleftarrow{2}\,\overleftarrow{\mathbf{3}}$
$\overrightarrow{\mathbf{4}}\,\overleftarrow{1}\,\overleftarrow{3}\,\overleftarrow{2}$	$\overleftarrow{1}\,\overrightarrow{\mathbf{4}}\,\overleftarrow{3}\,\overleftarrow{2}$	$\overleftarrow{1}\,\overleftarrow{3}\,\overleftarrow{\mathbf{4}}\,\overleftarrow{2}$	$\overleftarrow{1}\,\overrightarrow{\mathbf{3}}\,\overleftarrow{2}\,\overleftarrow{4}$
$\overleftarrow{3}\,\overleftarrow{1}\,\overleftarrow{2}\,\overleftarrow{\mathbf{4}}$	$\overleftarrow{3}\,\overleftarrow{1}\,\overleftarrow{\mathbf{4}}\,\overleftarrow{2}$	$\overleftarrow{3}\,\overleftarrow{\mathbf{4}}\,\overleftarrow{1}\,\overleftarrow{2}$	$\overleftarrow{4}\,\overleftarrow{3}\,\overleftarrow{1}\,\overleftarrow{\mathbf{2}}$
$\overrightarrow{\mathbf{4}}\,\overrightarrow{3}\,\overleftarrow{2}\,\overleftarrow{1}$	$\overrightarrow{3}\,\overrightarrow{\mathbf{4}}\,\overleftarrow{2}\,\overleftarrow{1}$	$\overrightarrow{3}\,\overleftarrow{2}\,\overrightarrow{\mathbf{4}}\,\overleftarrow{1}$	$\overrightarrow{\mathbf{3}}\,\overleftarrow{2}\,\overleftarrow{1}\,\overrightarrow{4}$
$\overleftarrow{2}\,\overrightarrow{3}\,\overleftarrow{1}\,\overleftarrow{\mathbf{4}}$	$\overleftarrow{2}\,\overrightarrow{3}\,\overrightarrow{\mathbf{4}}\,\overleftarrow{1}$	$\overleftarrow{2}\,\overleftarrow{\mathbf{4}}\,\overrightarrow{3}\,\overleftarrow{1}$	$\overleftarrow{4}\,\overleftarrow{2}\,\overrightarrow{\mathbf{3}}\,\overleftarrow{1}$
$\overrightarrow{\mathbf{4}}\,\overleftarrow{2}\,\overleftarrow{1}\,\overrightarrow{3}$	$\overleftarrow{2}\,\overrightarrow{\mathbf{4}}\,\overleftarrow{1}\,\overrightarrow{3}$	$\overleftarrow{2}\,\overleftarrow{1}\,\overrightarrow{\mathbf{4}}\,\overrightarrow{3}$	$\overleftarrow{2}\,\overleftarrow{1}\,\overrightarrow{3}\,\overrightarrow{4}$

c. The permutations of $\{1, 2, 3, 4\}$ generated in lexicographic order. (Read horizontally.)

1234	1243	1324	1342	1423	1432
2134	2143	2314	2341	2413	2431
3124	3142	3214	3241	3412	3421
4123	4132	4213	4231	4312	4321

3. 1223, 1232, 1322, 2123, 2132, 2213, 2231, 2312, 2321, 3122, 3212, 3221.

4. a. For $n = 2$:

12	21

For $n = 3$ (read along the rows):

123	213
312	132
231	321

For $n = 4$ (read along the rows):

1234	2134	3124	1324	2314	3214
4231	2431	3421	4321	2341	3241
4132	1432	3412	4312	1342	3142
4123	1423	2413	4213	1243	2143

b. Let $C(n)$ be the number of times the algorithm writes a new permutation (on completion of the recursive call when $n = 1$). We have the following recurrence for $C(n)$:

$$C(n) = \sum_{i=1}^{n} C(n-1) \quad \text{or} \quad C(n) = nC(n-1) \text{ for } n > 1, \quad C(1) = 1.$$

Its solution (see Section 2.4) is $C(n) = n!$. The fact that all the permutations generated by the algorithm are distinct, can be proved by mathematical induction.

c. We have the following recurrence for the number of swaps $S(n)$:

$$S(n) = \sum_{i=1}^{n} (S(n-1)+1) \quad \text{or} \quad S(n) = nS(n-1)+n \quad \text{for } n > 1, \quad S(1) = 0.$$

Although it can be solved by backward substitution, this is easier to do after dividing both hand sides by $n!$

$$\frac{S(n)}{n!} = \frac{S(n-1)}{(n-1)!} + \frac{1}{(n-1)!} \quad \text{for } n > 1, \quad S(1) = 0$$

and substituting $T(n) = \frac{S(n)}{n!}$ to obtain the following recurrence:

$$T(n) = T(n-1) + \frac{1}{(n-1)!} \quad \text{for } n > 1, \quad T(1) = 0.$$

Solving the last recurrence by backward substitutions yields

$$T(n) = T(1) + \sum_{i=1}^{n-1} \frac{1}{i!} = \sum_{i=1}^{n-1} \frac{1}{i!}.$$

On returning to variable $S(n) = n!T(n)$, we obtain

$$S(n) = n! \sum_{i=1}^{n-1} \frac{1}{i!} \approx n!(e - 1 - \frac{1}{n!}) \in \Theta(n!).$$

5. Generate all the subsets of a four-element set $A = \{a_1, a_2, a_3, a_4\}$ bottom up:

n	subsets							
0	$\varnothing$							
1	$\varnothing$	$\{a_1\}$						
2	$\varnothing$	$\{a_1\}$	$\{a_2\}$	$\{a_1, a_2\}$				
3	$\varnothing$	$\{a_1\}$	$\{a_2\}$	$\{a_1, a_2\}$	$\{a_3\}$	$\{a_1, a_3\}$	$\{a_2, a_3\}$	$\{a_1, a_2, a_3\}$
4	$\varnothing$	$\{a_1\}$	$\{a_2\}$	$\{a_1, a_2\}$	$\{a_3\}$	$\{a_1, a_3\}$	$\{a_2, a_3\}$	$\{a_1, a_2, a_3\}$
	$\{a_4\}$	$\{a_1, a_4\}$	$\{a_2, a_4\}$	$\{a_1, a_2, a_4\}$	$\{a_3, a_4\}$	$\{a_1, a_3, a_4\}$	$\{a_2, a_3, a_4\}$	$\{a_1, a_2, a_3, a_4\}$

Generate all the subsets of a four-element set $A = \{a_1, a_2, a_3, a_4\}$ with bit vectors:

bit strings	0000	0001	0010	0011	0100	0101	0110	0111
subsets	$\varnothing$	$\{a_4\}$	$\{a_3\}$	$\{a_3, a_4\}$	$\{a_2\}$	$\{a_2, a_4\}$	$\{a_2, a_3\}$	$\{a_2, a_3, a_4\}$
bit strings	1000	1001	1010	1011	1100	1101	1110	1111
subsets	$\{a_1\}$	$\{a_1, a_4\}$	$\{a_1, a_3\}$	$\{a_1, a_3, a_4\}$	$\{a_1, a_2\}$	$\{a_1, a_2, a_4\}$	$\{a_1, a_2, a_3\}$	$\{a_1, a_2, a_3, a_4\}$

6. Establish the correspondence between subsets of $A = \{a_1, ..., a_n\}$ and bit strings $b_1...b_n$ of length n by associating bit i with the presence or absence of element a_{n-i+1} for $i = 1, ..., n$.

7. **Algorithm** *BitstringsRec*(n)
//Generates recursively all the bit strings of a given length
//Input: A positive integer n
//Output: All bit strings of length n as contents of global array $B[0..n-1]$
if $n = 0$
    print(B)
else
    $B[n-1] \leftarrow 0$; *BitstringsRec*$(n-1)$
    $B[n-1] \leftarrow 1$; *BitstringsRec*$(n-1)$

8. **Algorithm** *BitstringsNonrec*(n)
//Generates nonrecursively all the bit strings of a given length
//Input: A positive integer n

```
//Output: All bit strings of length n as contents of global array B[0..n-1]
for i ← 0 to n − 1 do
    B[i] = 0
repeat
    print(B)
    k ← n − 1
    while k ≥ 0 and B[k] = 1
        k ← k − 1
    if k ≥ 0
        B[k] ← 1
        for i ← k + 1 to n − 1 do
            B[i] ← 0
until k = −1
```

9. a. The Gray code for $n = 3$ is given at the end of the section:

$$000 \quad 001 \quad 011 \quad 010 \quad 110 \quad 111 \quad 101 \quad 100.$$

Following the $BRGC(n)$ algorithm, we obtain the binary reflected Gray code for $n = 4$ as follows:

$L1$	000	001	011	010	110	111	101	100								
$L2$	100	101	111	110	010	011	001	000								
L	0000	0001	0011	0010	0110	0111	0101	0100	1100	1101	1111	1110	1010	1011	1001	1000

b. Tracing the nonrecursive algorithm to generate the binary reflexive Gray code of order 4 given in the problem's statement, we obtain the following.

i	0	1	2	3	4	5	6	7
i in binary	0	1	10	11	100	101	110	111
Gray code	0000	0001	0011	0010	0110	0111	0101	0100
i	8	9	10	11	12	13	14	15
i in binary	1000	1001	1010	1011	1100	1101	1110	1111
Gray code	1100	1101	1111	1110	1010	1011	1001	1000

10. Here is a recursive algorithm from "Problems on Algorithms" by Ian Parberry [Par95, p.120]:

call $Choose(1, k)$ where

Algorithm $Choose(i, k)$
//Generates all k-subsets of $\{i, i+1, ..., n\}$ stored in global array $A[1..k]$
//in descending order of their components

```
if k = 0
    print(A)
else
    for j ← i to n − k + 1 do
        A[k] ← j
        Choose(j + 1, k − 1)
```

11. a. Number the disks from 1 to n in increasing order of their size. The disk movements will be represented by a tuple of n bits, in which the bits will be counted right to left so that the rightmost bit will represent the movements of the smallest disk and the leftmost bit will represent the movements of the largest disk. Initialize the tuple with all 0's. For each move in the puzzle's solution, flip the ith bit if the move involves the ith disk.

    b. Use the correspondence described in part a between bit strings of the binary reflected Gray code and the disk moves in the Tower of Hanoi puzzle with the following additional rule for situations when there is a choice of where to place a disk: When faced with a choice in placing a disk, always place an odd numbered disk on top of an even numbered disk; if an even numbered disk is not available, place the odd numbered disk on an empty peg. Similarly, place an even numbered disk on an odd disk, if available, or else on an empty peg.

12. The problem can be solved by the following recursive algorithm for pushing the buttons numbered from 1 to n. If $n = 1$ and the light bulb is not turned on, push button 1. If $n > 1$ and the light bulb is not turned on, push recursively the first $n - 1$ buttons. If this fails to turn the light bulb on, push button n and then push recursively the first $n - 1$ buttons again. The recurrence for the number of button pushes in the worst case is

$$M(n) = 2M(n-1) + 1 \quad \text{for } n > 1, \quad M(1) = 1.$$

    It is identical to the recurrence for the Tower of Hanoi puzzle discussed in Section 2.4, whose solution is $M(n) = 2^n - 1$.

    Alternatively, since a switch can be in one of the two states, it can be thought of as a bit in an n-bit string in which 0 and 1 represent, say, the initial and opposite states of the switch, respectively. The total number of such bit strings (switch configurations) is equal to 2^n; one of them represents an initial state, the remaining $2^n - 1$ bit strings contain the one that will turn on the light bulb. In the worst case, all these $2^n - 1$ switch combinations will have to be checked. To accomplish this with the minimum number of button pushes, every push must produce a new switch combination. In particular, we can take advantage of the binary reflected Gray code as follows. Number the switches from 1 to n right to left and

use the sequence of the Gray code's bit strings for guidance which buttons to push: if the next bit string differs from its immediate predecessor in the ith bit from the right, push button number i. For example, for $n = 4$, the Gray code is

0000	0001	0011	0010	0110	0111	0101	0100
1100	1101	1111	1110	1010	1011	1001	1000

and it guids to push the buttons in the following sequence:

$$121312141213121.$$

Exercises 4.4

1. A stick n inches long needs to be cut into n 1-inch pieces. Outline an algorithm that performs this task with the minimum number of cuts if several pieces of the stick can be cut at the same time. Also give a formula for the minimum number of cuts.

2. Design a decrease-by-half algorithm for computing $\lfloor \log_2 n \rfloor$ and determine its time efficiency.

3. a. What is the largest number of key comparisons made by binary search in searching for a key in the following array?

3	14	27	31	39	42	55	70	74	81	85	93	98

   b. List all the keys of this array that will require the largest number of key comparisons when searched for by binary search.

   c. Find the average number of key comparisons made by binary search in a successful search in this array. Assume that each key is searched for with the same probability.

   d. Find the average number of key comparisons made by binary search in an unsuccessful search in this array. Assume that searches for keys in each of the 14 intervals formed by the array's elements are equally likely.

4. Estimate how many times faster an average successful search will be in a sorted array of one million elements if it is done by binary search versus sequential search.

5. The time efficiency of sequential search does not depend on whether a list is implemented as an array or as a linked list. Is it also true for searching a sorted list by binary search?

6. a. Design a version of binary search that uses only two-way comparisons such as $\leq$ and $=$. Implement your algorithm in the language of your choice and carefully debug it: such programs are notorious for being prone to bugs.

   b. Analyze the time efficiency of the two-way comparison version designed in part a.

7. A version of the popular problem-solving task involves presenting people with an array of 42 pictures—seven rows of six pictures each—and asking them to identify the target picture by asking questions that can be answered yes or no. Further, people are then required to identify the picture with as few questions as possible. Suggest the most efficient algorithm for this problem and indicate the largest number of questions that may be necessary.

8. Consider ***ternary search***—the following algorithm for searching in a sorted array $A[0..n-1]$. If $n = 1$, simply compare the search key K with the single element of the array; otherwise, search recursively by comparing K with $A[\lfloor n/3 \rfloor]$, and if K is larger, compare it with $A[\lfloor 2n/3 \rfloor]$ to determine in which third of the array to continue the search.

   a. What design technique is this algorithm based on?

   b. Set up a recurrence for the number of key comparisons in the worst case. You may assume that $n = 3^k$.

   c. Solve the recurrence for $n = 3^k$.

   d. Compare this algorithm's efficiency with that of binary search.

9. An array $A[0..n-2]$ contains $n-1$ integers from 1 to n in increasing order. (Thus one integer in this range is missing.) Design the most efficient algorithm you can to find the missing integer and indicate its time efficiency.

10. a. Write a pseudocode for the divide-into-three algorithm for the fake-coin problem. Make sure that your algorithm handles properly all values of n, not only those that are multiples of 3.

    b. Set up a recurrence relation for the number of weighings in the divide-into-three algorithm for the fake-coin problem and solve it for $n = 3^k$.

    c. For large values of n, about how many times faster is this algorithm than the one based on dividing coins into two piles? Your answer should not depend on n.

11. a. Apply the Russian peasant algorithm to compute $26 \cdot 47$.

    b. From the standpoint of time efficiency, does it matter whether we multiply n by m or m by n by the Russian peasant algorithm?

12. a. Write pseudocode for the Russian peasant multiplication algorithm.

    b. What is the time efficiency class of Russian peasant multiplication?

13. Find $J(40)$—the solution to the Josephus problem for $n = 40$.

14. Prove that the solution to the Josephus problem is 1 for every n that is a power of 2.

15. ▶ For the Josephus problem,

    a. compute $J(n)$ for $n = 1, 2, ..., 15$.

b. discern a pattern in the solutions for the first fifteen values of n and prove its general validity.

c. prove the validity of getting $J(n)$ by a one-bit cyclic shift left of the binary representation of n.

Hints to Exercises 4.4

1. Take care of the length of the longest piece present.

2. If the instance of size n is to compute $\lfloor \log_2 n \rfloor$, what is the instance of size $n/2$? What is the relationship between the two?

3. a. Take advantage of the formula that gives the immediate answer.

   (b)–(d) The most efficient prop for answering such questions is a binary search tree that mirrors the algorithm's operations in searching for an arbitrary search key.

4. Estimate the ratios of the number of key comparisons made by sequential search to the average number made by binary search in successful searches.

5. How would you reach the middle element in a linked list?

6. a. Use the comparison $K \leq A[m]$ where $m \leftarrow \lfloor (l + r)/2 \rfloor$ until $l = r$. Then check whether the search is successful or not.

   b. The analysis is almost identical to that of the text's version of binary search.

7. Number the pictures and use this numbering in your questions.

8. The algorithm is quite similar to binary search, of course. In the worst case, how many key comparisons does it make on each iteration and what fraction of the array remains to be processed?

9. Start by comparing the middle element $A[m]$ with $m + 1$.

10. It is obvious how one needs to proceed if $n \bmod 3 = 0$ or $n \bmod 3 = 1$; it is somewhat less so if $n \bmod 3 = 2$.

11. a. Trace the algorithm for the numbers given as it is done in the text for another input (see Figure 4.11b).

    b. How many iterations does the algorithm perform?

12. You may implement the algorithm either recursively or nonrecursively.

13. The fastest way to the answer the question is to use the formula that exploits the binary representation of n, which is mentioned at the end of the section.

14. Use the binary representation of n.

15. a. Use forward substitutions (see Appendix B) into the recurrence equations given in the text.

b. On observing the pattern in the first 15 values of n obtained in part (a), express it analytically. Then prove its validity by mathematical induction.

c. Start with the binary representation of n and translate into binary the formula for $J(n)$ obtained in part (b).

Solutions to Exercises 4.4

1. Since cutting several pieces of a given stick at the same time is allowed, we need to concern ourselves only with finding a cutting algorithm that reduces the size of the longest piece present to size 1. This implies that on each iteration an optimal algorithm must cut the longest piece—and simultaneously all the other pieces whose size is greater than 1—by half (or as close to this as possible). That is, it cuts every piece of size $l > 1$ into two pieces of lengths $\lceil l/2 \rceil$ and $\lfloor l/2 \rfloor$, respectively. The iterations stop after the longest—and, hence, all the other pieces of the stick—has length 1. The number of cuts (iterations) such an optimal algorithm makes for an n-unit stick is equal to $\lceil \log_2 n \rceil$, which is the least k such that $2^k \geq n$. More formally, the number of cut $C(n)$ can be obtained by solving the recurrence

$$C(n) = C(\lceil n/2 \rceil) + 1 \quad \text{for } n > 1, \quad C(1) = 0.$$

2. **Algorithm** *LogFloor*(n)
   //Input: A positive integer n
   //Output: Returns $\lfloor \log_2 n \rfloor$
   if $n = 1$ **return** 0
   else return *LogFloor*$(\lfloor \frac{n}{2} \rfloor) + 1$

   The algorithm is almost identical to the algorithm for computing the number of binary digits, which was investigated in Section 2.4. The recurrence relation for the number of additions is

$$A(n) = A(\lfloor n/2 \rfloor) + 1 \quad \text{for } n > 1, \qquad A(1) = 0.$$

   Its solution is $A(n) = \lfloor \log_2 n \rfloor \in \Theta(\log n)$.

3. a. According to formula (4.5), $C_{worst}(13) = \lceil \log_2(13 + 1) \rceil = 4$.

   b.

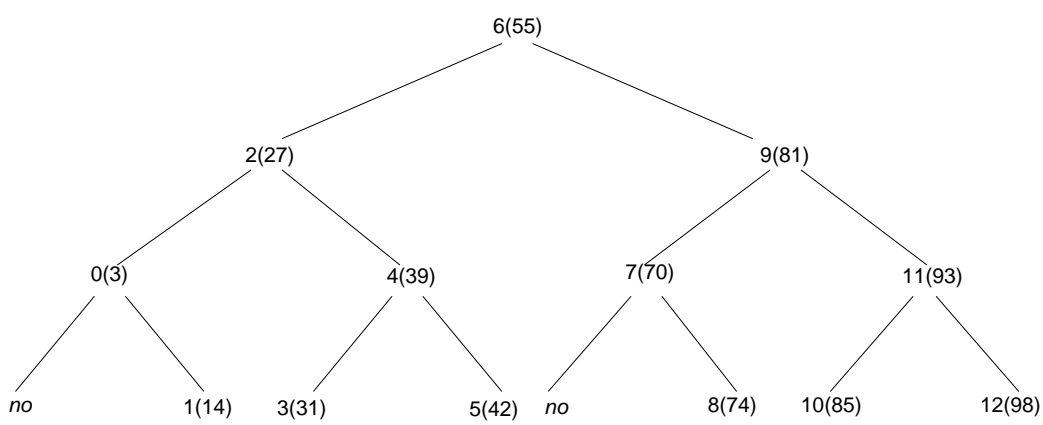

In the comparison tree below, the first number indicates the element's index, the second one is its value:

The searches for each of the elements on the last level of the tree, i.e., the elements in positions 1(14), 3(31), 5(42), 8(74), 10(85), and 12(98) will require the largest number of key comparisons.

c. $C_{avg}^{yes} = \frac{1}{13} \cdot 1 \cdot 1 + \frac{1}{13} \cdot 2 \cdot 2 + \frac{1}{13} \cdot 3 \cdot 4 + \frac{1}{13} \cdot 4 \cdot 6 = \frac{41}{13} \approx 3.2.$

d. $C_{avg}^{no} = \frac{1}{14} \cdot 3 \cdot 2 + \frac{1}{14} \cdot 4 \cdot 12 = \frac{54}{14} \approx 3.9.$

4. For the successful search, the ratio in question can be estimated as follows:

$$\frac{C_{avg}^{seq.}(n)}{C_{avg}^{bin.}(n)} \approx \frac{n/2}{\log_2 n} = (\text{for } n = 10^6)\frac{10^6/2}{\log_2 10^6} = \frac{1}{2 \cdot 6}\frac{10^6}{\log_2 10} \approx 25,000.$$

5. Unlike an array, where any element can be accessed in constant time, reaching the middle element in a linked list is a $\Theta(n)$ operation. Hence, though implementable in principle, binary search would be a horribly inefficient algorithm for searching in a (sorted) linked list.

6. a. Here is pseudocode of the algorithm in question.

```
Algorithm TwoWayBinary Search(A[0..n − 1], K)
//Implements binary search with two-way comparisons
//Input: A sorted array A[0..n − 1] and a search key K
//Output: An index of the array's element equal to K
//        or -1 if there is no such element.
l ← 0;   r ← n − 1
while l < r do
        m ← ⌊(l + r)/2⌋
        if K ≤ A[m]
            r ← m
        else l ← m + 1
if K = A[l] return l
else return -1
```

b. Algorithm *TwoWayBinarySearch* makes $\lceil \log_2 n \rceil + 1$ two-way comparisons in the worst case, which is obtained by solving the recurrence $C_w(n) = C_w(\lceil n/2 \rceil) + 1$ for $n > 1$, $C_w(1) = 1$. Also note that the best-case efficiency of this algorithm is not in $\Theta(1)$ but in $\Theta(\log n)$.

7. Apply a two-way comparison version of binary search using the picture numbering. That is, assuming that pictures are numbered from 1 to 42, start with a question such as "Is the picture's number > 21?". The largest number of questions that may be required is 6. (Because the search can be assumed successful, one less comparison needs to be made than in *TwoWayBinarySearch*, yielding here $\lceil \log_2 42 \rceil = 6$.)

8. a. The algorithm is based on the decrease-by-a constant factor (equal to 3) strategy.

   b. $C(n) = 2 + C(n/3)$ for $n = 3^k$ $(k > 0)$, $C(1) = 1$.

   c. $C(3^k) = 2 + C(3^{k-1})$ [sub. $C(3^{k-1}) = 2 + C(3^{k-2})$]
   $= 2 + [2 + C(3^{k-2})] = 2 \cdot 2 + C(3^{k-2}) =$ [sub. $C(3^{k-2}) = 2 + C(3^{k-3})$]
   $= 2 \cdot 2 + [2 + C(3^{k-3})] = 2 \cdot 3 + C(3^{k-3}) = ... = 2i + C(3^{k-i}) = ... =$
   $2k + C(3^{k-k}) = 2\log_3 n + 1$.

   d. We have to compare this formula with the worst-case number of key comparisons in the binary search, which is about $\log_2 n + 1$. Since

$$2\log_3 n + 1 = 2\frac{\log_2 n}{\log_2 3} + 1 = \frac{2}{\log_2 3}\log_2 n + 1$$

   and $2/\log_2 3 > 1$, binary search has a smaller multiplicative constant and hence is more efficient (by about the factor of $2/\log_2 3$) in the worst case, although both algorithms belong to the same logarithmic class.

9. The problem can be solved by the decrease-by-half algorithm that is based on following observation. Compare the middle element $A[m]$ with $m + 1$: if $A[m] = m + 1$, the missing number is larger than $m + 1$ and therefore should be searched for in the second half of the array; otherwise (i.e., if $A[m] > m + 1$), it should be searched for in the first half of the array). Here is pseudocode for a nonrecursive version of the algorithm.

```
Algorithm MissingNumber(A[0..n − 2])
//Input: An increasing array of n − 1 integers in the range from 1 to n
//Output: An integer from 1 to n that is not in the array
l ← 0;   r ← n − 2
while l < r do
        m ← ⌊(l + r)/2⌋
        if A[m] = m + 1
            l ← m + 1
        else r ← m − 1
if A[l] = l + 1 return l + 2
else return l + 1
```

   Note: The algorithm computing the missing number as the difference between $n(n+1)/2$ and the sum of the array's elements is obviously linear and hence less efficient than the logarithmic algorithm given above. But it has an advantage of not requiring the array's elements be sorted.

10. a. If n is a multiple of 3 (i.e., $n \bmod 3 = 0$), we can divide the coins into three piles of $n/3$ coins each and weigh two of the piles. If $n = 3k + 1$

(i.e., $n \bmod 3 = 1$), we can divide the coins into the piles of sizes k, k, and $k+1$ or $k+1$, $k+1$, and $k-1$. (We will use the second option.) Finally, if $n = 3k+2$ (i.e., $n \bmod 3 = 2$), we will divide the coins into the piles of sizes $k+1$, $k+1$, and k. The following pseudocode assumes that there is exactly one fake coin among the coins given and that the fake coin is lighter than the other coins.

if $n = 1$ the coin is fake
else divide the coins into three piles of $\lceil n/3 \rceil$, $\lceil n/3 \rceil$, and $n - 2\lceil n/3 \rceil$ coins
    weigh the first two piles
    if they weigh the same
        discard all of them and continue with the coins of the third pile
    else continue with the lighter of the first two piles

b. The recurrence relation for the number of weighing $W(n)$ needed in the worst case is as follows:

$$W(n) = W(\lceil n/3 \rceil) + 1 \quad \text{for } n > 1, \quad W(1) = 0.$$

For $n = 3^k$, the recurrence becomes $W(3^k) = W(3^{k-1}) + 1$. Solving it by backward substitutions yields $W(3^k) = k = \log_3 n$.

c. The ratio of the numbers of weighings in the worst case can be approximated for large values of n by

$$\frac{\log_2 n}{\log_3 n} = \frac{\log_2 n}{\log_3 2 \log_2 n} = \log_2 3 \approx 1.6.$$

11. a. Compute $26 \cdot 47$ by the multiplication à la russe algorithm:

n	m	
26	47	
13	94	94
6	188	
3	376	376
1	752	752
		1,222

b. Multiplication à la russe does $\lfloor \log_2 n \rfloor$ iterations to compute $n \cdot m$ and $\lfloor \log_2 m \rfloor$ to compute $m \cdot n$.

12. a. Here are pseudocodes for the nonrecursive and recurisive implementations of multiplication à la russe

Algorithm *Russe*(n, m)
//Implements multiplication à la russe nonrecursively
//Input: Two positive integers n and m
//Output: The product of n and m
$p \leftarrow 0$
while $n \neq 1$ **do**
  if $n \bmod 2 = 1 \quad p \leftarrow p + m$
  $n \leftarrow \lfloor n/2 \rfloor$
  $m \leftarrow 2 * m$
return $p + m$

Algorithm *RusseRec*(n, m)
//Implements multiplication à la russe recursively
//Input: Two positive integers n and m
//Output: The product of n and m
if $n \bmod 2 = 0$ **return** *RusseRec*$(n/2, 2m)$
else if $n = 1$ **return** m
else return *RusseRec*$((n-1)/2, 2m) + m$

b. The time efficiency class of multiplication à la russe is $\Theta(\log n)$ where n is the first factor of the product. As a function of b, the number of binary digits of n, it is $\Theta(b)$.

13. Using the fact that $J(n)$ can be obtained by a one-bit left cyclic shift of n, we get the following for $n = 40$:

$$J(40) = J(101000_2) = 10001_2 = 17.$$

14. We can use the fact that $J(n)$ can be obtained by a one-bit left cyclic shift of n. If $n = 2^k$, where k is a nonnegative integer, then $J(2^k) = J(1\underbrace{0...0}_{k \text{ zeros}})_2$ $= 1$.

15. a. Using the initial condition $J(1) = 1$ and the recurrences $J(2k) = 2J(k) - 1$ and $J(2k+1) = 2J(k) + 1$ for even and odd values of n, respectively, we obtain the following values of $J(n)$ for $n = 1, 2, ..., 15$:

n	1	2	3	4	5	6	7	8	9	10	11	12	13	14	15
$J(n)$	1	1	3	1	3	5	7	1	3	5	7	9	11	13	15

b. On inspecting the values obtained in part (a), it is not difficult to observe that for the n's values between consecutive powers of 2, i.e., for

$2^k \le n < 2^{k+1}$ $(k = 0, 1, 2, 3)$ or $n = 2^k + i$ where $i = 0, 1, ..., 2^k - 1$, the corresponding values of $J(n)$ run the range of odd numbers from 1 to $2^{k+1} - 1$. This observation can be expressed by the formula

$$J(2^k + i) = 2i + 1 \quad \text{for } i = 0, 1, ..., 2^k - 1.$$

We'll prove that this formula solves the recurrences of the Josephus problem for any nonnegative integer k by induction on k. For the basis value $k = 0$, we have $J(2^0 + 0) = 2 \cdot 0 + 1 = 1$ as it should for the initial condition. Assuming that for a given nonnegative integer k and for every $i = 0, 1, ..., 2^k - 1$, $J(2^k + i) = 2i + 1$, we need to show that

$$J(2^{k+1} + i) = 2i + 1 \quad \text{for } i = 0, 1, ..., 2^{k+1} - 1.$$

If i is even, it can be represented as $2j$ where $j = 0, 1, ..., 2^k - 1$. Then we obtain

$$J(2^{k+1} + i) = J(2(2^k + j)) = 2J(2^k + j) - 1$$

and, using the induction's assumption, we can continue as follows

$$2J(2^k + j) - 1 = 2[2j + 1] - 1 = 2i + 1.$$

If i is odd, it can be expressed as $2j + 1$ where $0 \le j < 2^k$. Then we obtain

$$J(2^{k+1} + i) = J(2^{k+1} + 2j + 1) = J(2(2^k + j) + 1) = 2J(2^k + j) + 1$$

and, using the induction's assumption, we can continue as follows

$$2J(2^k + j) + 1 = 2[2j + 1] + 1 = 2i + 1.$$

c. Let $n = (b_k b_{k-1} ... b_0)_2$ where the first binary digit b_k is 1. In the n's representation used in part (b), $n = 2^k + i$, $i = (b_{k-1} ... b_0)_2$. Further, as proved in part (b),

$$J(n) = 2i + 1 = (b_{k-1} ... b_0 0)_2 + 1 = (b_{k-1} ... b_0 1)_2 = (b_{k-1} ... b_0 b_k)_2,$$

which is a one-bit left cyclic shift of $n = (b_k b_{k-1} ... b_0)_2$.

Note: The solutions to Problem 15 are from Graham, R.L., Knuth, D.E. and Patashnik, O. *Concrete Mathematics: a Foundation for Computer Science*, 2nd ed. Addison-Wesley, 1994.

Exercises 4.5

1. a. If we measure an instance size of computing the greatest common divisor of m and n by the size of the second number n, by how much can the size decrease after one iteration of Euclid's algorithm?

   b. Prove that an instance size will always decrease at least by a factor of two after two successive iterations of Euclid's algorithm.

2. Apply quickselect to find the median of the list of numbers 9, 12, 5, 17, 20, 30, 8.

3. Write pseudocode for a nonrecursive implementation of quickselect.

4. Derive the formula underlying interpolation search.

5. $\triangleright$ Give an example of the worst-case input for interpolation search and show that the algorithm is linear in the worst case.

6. a. Find the smallest value of n for which $\log_2 \log_2 n + 1$ is greater than 6.

   b. Determine which, if any, of the following assertions are true:

   i. $\log \log n \in o(\log n)$ ii. $\log \log n \in \Theta(\log n)$ iii. $\log \log n \in \Omega(\log n)$.

7. a. Outline an algorithm for finding the largest key in a binary search tree. Would you classify your algorithm as a variable-size-decrease algorithm?

   b. What is the time efficiency class of your algorithm in the worst case?

8. a. Outline an algorithm for deleting a key from a binary search tree. Would you classify this algorithm as a variable-size-decrease algorithm?

   b. What is the time efficiency class of your algorithm?

9. Outline a variable-size-decrease algorithm for constructing an Eulerian circuit in a connected graph with all vertices of even degrees.

10. *Misere one-pile Nim* Consider the so-called ***misere version*** of the one-pile Nim, in which the player taking the last chip looses the game. All the other conditions of the game remain the same, i.e., the pile contains n chips and on each move a player takes at least one but no more than m chips. Identify the winning and loosing positions (for the player to move) in this game.

11. $\triangleright$a. *Moldy chocolate* Two payers take turns by breaking an $m \times n$ chocolate bar, which has one spoiled 1-by-1 square. Each break must be a single straight line cutting all the way across the bar along the boundaries between the squares. After each break, the player who broke the bar last

eats the piece that does not contain the spoiled corner. The player left with the spoiled square loses the game. Is it better to go first or second in this game?

b. Write an interactive program to play this game with the computer. Your program should make a winning move in a winning position and a random legitimate move in a loosing position.

12. ▷ *Flipping pancakes* There are n pancakes all of different sizes that are stacked on top of each other. You are allowed to slip a flipper under one of the pancakes and flip over the whole stack above the flipper. The purpose is to arrange pancakes according to their size with the biggest at the bottom. (You can see a visualization of this puzzle on the *Interactive Mathematics Miscellany and Puzzles* site [Bog].) Design an algorithm for solving this puzzle.

13. ▷ You need to search for a given number in an $n \times n$ matrix in which every row and every column is sorted in increasing order. Can you design a $O(n)$ algorithm for this problem? [Laa10]

Hints to Exercises 4.5

1. a. The answer follows immediately from the formula underlying Euclid's algorithm.

   b. Let $r = m \bmod n$. Investigate two cases of r's value relative to n's value.

2. Trace the algorithm on the input given, as is done in the section for another input.

3. The nonrecursive version of the algorithm was applied to a particular instance in the section's example.

4. Write an equation of the straight line through the points $(l, A[l])$ and $(r, A[r])$ and find the x coordinate of the point on this line whose y coordinate is v.

5. Construct an array for which interpolation search decreases the remaining subarray by one element on each iteration.

6. a. Solve the inequality $\log_2 \log_2 n + 1 > 6$.

   b. Compute $\lim_{n\to\infty} \frac{\log \log n}{\log n}$. Note that to within a constant multiple, you can consider the logarithms to be natural, i.e., base e.

7. a. The definition of the binary search tree suggests such an algorithm.

   b. What is the worst-case input for your algorithm? How many key comparisons does it make on such an input?

8. a. Consider separately three cases: (i) the key's node is a leaf, (ii) the key's node has one child, (iii) the key's node has two children.

   b. Assume that you know a location of the key to be deleted.

9. Starting at an arbitrary vertex of the graph, traverse a sequence of its untraversed edges until either all the edges are traversed or no untraversed edge is available.

10. Follow the plan used in the section for analyzing the normal version of the game.

11. Play several rounds of the game on the graph paper to become comfortable with the problem. Considering special cases of the spoiled square's location should help you to solve it.

12. Do yourself a favor: try to design an algorithm on your own. It does not have to be optimal, but it should be reasonably efficient.

13. Start by comparing the search number with the last element in the first row.

Solutions to Exercises 4.5

1. a. Since the algorithm uses the formula $\gcd(m, n) = \gcd(n, m \bmod n)$, the size of the new pair will be $m \bmod n$. Hence it can be any integer between 0 and $n-1$. Thus, the size n can decrease by any number between 1 and n.

   b. Two consecutive iterations of Euclid's algorithm are performed according to the following formulas:

   $$\gcd(m, n) = \gcd(n, r) = \gcd(r, n \bmod r) \quad \text{where } r = m \bmod n.$$

   We need to show that $n \bmod r \leq n/2$. Consider two cases: $r \leq n/2$ and $n/2 < r < n$. If $r \leq n/2$, then

   $$n \bmod r < r \leq n/2.$$

   If $n/2 < r < n$, then

   $$n \bmod r = n - r < n/2,$$

   too.

2. Since $n = 7$, $k = \lceil 7/2 \rceil = 4$ and $k - 1 = 3$. Applying quickselect with the Lomuto partitioning to the list 9, 12, 5, 17, 20, 30, 8, we obtain the following partition

0	1	2	3	4	5	6
9	12	5	17	20	30	8
s		i				
9	5	12	17	20	30	8
	s					i
9	5	8	17	20	30	12
		s				
8	5	**9**	17	20	30	12

0	1	2	3	4	5	6
s	i					
9	12	5	17	20	30	8
s		i				
9	12	5	17	20	30	8
	s		i			
9	5	12	17	20	30	8
	s					i
9	5	12	17	20	30	8
		s				
9	5	8	17	20	30	12
8	5	**9**	17	20	30	12

Since $s = 2 < k - 1$, we proceed with the right part of the list:

0	1	2	3	4	5	6
8	5	9	**17**	20	30	12
			s			i
			17	12	30	20
				s		i
			12	**17**	30	20

0	1	2	3	4	5	6
			s	i		
			17	20	30	12
			s			i
			17	20	30	12
				s		
			17	12	30	20
			12	**17**	30	20

Since $s = 4 > k - 1$, we proceed with the left part of the list, which has just one element 12, which is the median of the list

0	1	2	3	4	5	6
			s			
8	5	9	**12**	20	30	20

3. a. **Algorithm** *Quickselect*($A[0..n-1]$, k)
//Solves the selection problem by partition-based algorithm
//Input: An array $A[0..n-1]$ of orderable elements and integer k ($1 \leq k \leq n$)
//Output: The value of the kth smallest element in $A[0..n-1]$
$l \leftarrow 0$; $r \leftarrow n-1$
$A[n] \leftarrow \infty$ //append sentinel
while $l \leq r$ **do**
    $p \leftarrow A[l]$ //the pivot
    $i \leftarrow l$; $j \leftarrow r+1$
    repeat
        repeat $i \leftarrow i+1$ **until** $A[i] \geq p$
        repeat $j \leftarrow j-1$ **until** $A[j] \leq p$ **do**
        swap($A[i], A[j]$)
    until $i \geq j$
    swap($A[i], A[j]$) //undo last swap
    swap($A[l], A[j]$) //partition
    if $j > k-1$ $r \leftarrow j-1$
    else if $j < k-1$ $l \leftarrow j+1$
    else return $A[k-1]$

b. call *QuickselectRec*($A[0..n-1]$, k) where

Algorithm *QuickselectRec*($A[l..r]$, k)
//Solves the selection problem by recursive partition-based algorithm
//Input: A subarray $A[l..r]$ of orderable elements and
// integer k ($1 \leq k \leq r-l+1$)
//Output: The value of the kth smallest element in $A[l..r]$
$s \leftarrow$ *Partition*($A[l..r]$) //see Section 4.5; must return l if $l = r$
if $s > l+k-1$ *QuickselectRec*($A[l..s-1]$, k)
else if $s < l+k-1$ *QuickselectRec*($A[s+1..r]$, $k-1-s$)
else return $A[s]$

4. Using the standard form of an equation of the straight line through two given points, we obtain

$$y - A[l] = \frac{A[r] - A[l]}{r - l}(x - l).$$

Substituting a given value v for y and solving the resulting equation for x yields

$$x = l + \lfloor \frac{(v - A[l])(r - l)}{A[r] - A[l]} \rfloor$$

after the necessary round-off of the second term to guarantee index l to be an integer.

5. If $v = A[l]$ or $v = A[r]$, formula (4.4) will yield $x = l$ and $x = r$, respectively, and the search for v will stop successfully after comparing v with $A[x]$. If $A[l] < v < A[r]$,

$$0 < \frac{(v - A[l])(r - l)}{A[r] - A[l]} < r - l;$$

therefore

$$0 \leq \lfloor \frac{(v - A[l])(r - l)}{A[r] - A[l]} \rfloor \leq r - l - 1$$

and

$$l \leq l + \lfloor \frac{(v - A[l])(r - l)}{A[r] - A[l]} \rfloor \leq r - 1.$$

Hence, if interpolation search does not stop on its current iteration, it reduces the size of the array that remains to be investigated at least by one. Therefore, its worst-case efficiency is in $O(n)$. We want to show that it is, in fact, in $\Theta(n)$. Consider, for example, array $A[0..n-1]$ in which $A[0] = 0$ and $A[i] = n-1$ for $i = 1, 2, ..., n-1$. If we search for $v = n-1.5$ in this array by interpolation search, its kth iteration ($k = 1, 2, ..., n$) will have $l = 0$ and $r = n - k$. We will prove this assertion by mathematical induction on k. Indeed, for $k = 1$ we have $l = 0$ and $r = n - 1$. For the general case, assume that the assertion is correct for some iteration k ($1 \leq k < n$) so that $l = 0$ and $r = n - k$. On this iteration, we will obtain the following by applying the algorithm's formula

$$x = 0 + \lfloor \frac{((n - 1.5) - 0)(n - k)}{(n - 1) - 0} \rfloor.$$

Since

$$\frac{(n - 1.5)(n - k)}{(n - 1)} = \frac{(n - 1)(n - k) - 0.5(n - k)}{(n - 1)} = (n-k) - 0.5\frac{(n - k)}{(n - 1)} < (n-k)$$

and

$$\frac{(n - 1.5)(n - k)}{(n - 1)} = (n-k) - 0.5\frac{(n - k)}{(n - 1)} > (n-k) - \frac{(n - k)}{(n - 1)} \geq (n-k) - 1,$$

$$x = \lfloor \frac{(n - 1.5)(n - k)}{(n - 1) - 0} \rfloor = (n - k) - 1 = n - (k + 1).$$

Therefore $A[x] = A[n-(k+1)] = n-1$ (unless $k = n-1$), implying that $l = 0$ and $r = n-(k+1)$ on the next $(k+1)$ iteration. (If $k = n-1$, the assertion holds true for the next and last iteration, too: $A[x] = A[0] = 0$, implying that $l = 0$ and $r = 0$.)

6. a. We can solve the inequality $\log_2 \log_2 n + 1 > 6$ as follows:

$$\begin{aligned} \log_2 \log_2 n + 1 &> 6 \\ \log_2 \log_2 n &> 5 \\ \log_2 n &> 2^5 \\ n &> 2^{32} \ (> 4 \cdot 10^9). \end{aligned}$$

b. Using the formula $\log_a n = \log_a e \ln n$, we can compute the limit as follows:

$$\begin{aligned} \lim_{n\to\infty} \frac{\log_a \log_a n}{\log_a n} &= \lim_{n\to\infty} \frac{\log_a e \ln(\log_a e \ln n)}{\log_a e \ln n} = \lim_{n\to\infty} \frac{\ln \log_a e + \ln \ln n}{\ln n} \\ &= \lim_{n\to\infty} \frac{\ln \log_a e}{\ln n} + \lim_{n\to\infty} \frac{\ln \ln n}{\ln n} = 0 + \lim_{n\to\infty} \frac{\ln \ln n}{\ln n}. \end{aligned}$$

The second limit can be computed by using L'Hôpital's rule:

$$\lim_{n\to\infty} \frac{\ln \ln n}{\ln n} = \lim_{n\to\infty} \frac{[\ln \ln n]'}{[\ln n]'} = \lim_{n\to\infty} \frac{(1/\ln n)(1/n)}{1/n} = \lim_{n\to\infty} (1/\ln n) = 0.$$

Hence, $\log \log n \in o(\log n)$.

7. a. Recursively, go to the right subtree until a node with the empty right subtree is reached; return the key of that node. We can consider this algorithm as a variable-size-decrease algorithm: after each step to the right, we obtain a smaller instance of the same problem (whether we measure a tree's size by its height or by the number of nodes).

b. The worst-case efficiency of the algorithm is linear; we should expect its average-case efficiency to be logarithmic (see the discussion in Section 4.5).

8. a. This is an important and well-known algorithm. Case 1: If a key to be deleted is in a leaf, make the pointer from its parent to the key's node null. (If it doesn't have a parent, i.e., it is the root of a single-node tree, make the tree empty.) Case 2: If a key to be deleted is in a node with a single child, make the pointer from its parent to the key's node to point to

that child. (If the node to be deleted is the root with a single child, make its child the new root.) Case 3: If a key K to be deleted is in a node with two children, its deletion can be done by the following three-stage procedure. First, find the smallest key K' in the right subtree of the K's node. (K' is the immediate successor of K in the inorder traversal of the given binary tree; it can be also found by making one step to the right from the K's node and then all the way to the left until a node with no left subtree is reached). Second, exchange K and K'. Third, delete K in its new node by using either Case 1 or Case 2, depending on whether that node is a leaf or has a single child.

This algorithm is not a variable-size-decrease algorithm because it does not work by reducing the problem to that of deleting a key from a smaller binary tree.

b. Consider, as an example of the worst case input, the task of deleting the root from the binary tree obtained by successive insertions of keys 2, 1, n, $n-1, ..., 3$. Since finding the smallest key in the right subtree requires following a chain of $n-2$ pointers, the worst-case efficiency of the deletion algorithm is in $\Theta(n)$. Since the average height of a binary tree constructed from n random keys is a logarithmic function (see Section 5.6), we should expect the average-case efficiency of the deletion algorithm be logarithmic as well.

9. Starting at an arbitrary vertex of the graph, traverse a sequence of its untraversed edges until no untraversed edge is available from the vertex arrived at. The traversed path will be a circuit C. If C includes all the edges of the graph, the problem is solved. If it doesn't, remove the circuit C from the graph. The remaining subgraph G' will be connected and have only vertices with even degrees. Find a vertex v that belongs to both C and G'. (Such a vertex will always exist.) Starting at vertex v, find recursively an Euler circuit of the subgraph G' and splice C into it to get an Euler circuit of the graph given.

10. If $n = 1$, Player 1 (the player to move first) loses by definition of the misere game because s/he has no choice but to take the last chip. If $2 \leq n \leq m+1$, Player 1 wins by taking $n-1$ chips to leave Player 2 with one chip. If $n = m+2 = 1+(m+1)$, Player 1 loses because any legal move puts Player 2 in a winning position. If $m+3 \leq n \leq 2m+2$ (i.e., $2+(m+1) \leq n \leq 2(m+1)$), Player 1 can win by taking $(n-1) \bmod (m+1)$ chips to leave Player 2 with $m+2$ chips, which is a losing position for the player to move next. Thus, an instance is a losing position for Player 1 if and only if $n \bmod (m+1) = 1$. Otherwise, Player 1 wins by taking $(n-1) \bmod (m+1)$ chips; any deviation from this winning strategy puts the opponent in a winning position. The formal proof of the solution's correctness is by strong induction.

11. The problem is equivalent to the game of Nim, with the piles represented by the rows and columns of the bar between the spoiled square and the bar's edges. Thus, the Nim's theory outlined in the section identifies both winning positions and winning moves in this game. According to this theory, an instance of Nim is a winning one (for the player to move next) if and only if its binary digital sum contains at least one 1. In such a position, a wining move can be found as follows. Scan left to right the binary digital sum of the bit strings representing the number of chips in the piles until the first 1 is encountered. Let j be the position of this 1. Select a bit string with a 1 in position j—this is the pile from which some chips will be taken in a winning move. To determine the number of chips to be left in that pile, scan its bit string starting at position j and flip its bits to make the new binary digital sum contain only 0's.

    Note: Under the name of *Yucky Chocolate*, the special case of this problem—with the spoiled square in the bar's corner—is discussed, for example, by Yan Stuart in "Math Hysteria: Fun and Games with Mathematics," Oxford University Press, 2004. For such instances, the player going first loses if $m = n$, i.e., the bar has the square shape, and wins if $m \neq n$. Here is a proof by strong induction, which doesn't involve binary representations of the pile sizes. If $m = n = 1$, the player moving first looses by the game's definition. Assuming that the assertion is true for every k-by-k square bar for all $k \leq n$, consider the $n+1$-by-$n+1$ bar. Any move (i.e., a break of the bar) creates a rectangular bar with one side of size $k \leq n$ and the other side's size remaining $n + 1$. The second player can always follow with a break creating a k-by-k square bar with a spoiled corner, which is a loosing instance by the inductive assumption. And if $m \neq n$, the first player can always "even" the bar by creating the square with the side's size $\min\{m, n]$, putting the second player in a losing position.

12. Here is a decrease-and-conquer algorithm for this problem. Repeat the following until the problem is solved: Find the largest pancake that is out of order. (If there is none, the problem is solved.) If it is not on the top of the stack, slide the flipper under it and flip to put the largest pancake on the top. Slide the flipper under the first-from-the-bottom pancake that is not in its proper place and flip to increase the number of pancakes in their proper place at least by one.

    The number of flips needed by this algorithm in the worst case is $W(n) = 2n - 3$, where $n \geq 2$ is the number of pancakes. Here is a proof of this assertion by mathematical induction. For $n = 2$, the assertion is correct: the algorithm makes one flip for a two-pancake stack with a larger pancake on the top, and it makes no flips for a two-pancake stack with a larger pancake at the bottom. Assume now that the worst-case number of flips for some value of $n \geq 2$ is given by the formula $W(n) = 2n - 3$.

Consider an arbitrary stack of $n+1$ pancakes. With two flips or less, the algorithm puts the largest pancake at the bottom of the stack, where it doesn't participate in any further flips. Hence, the total number of flips needed for any stack of $n+1$ pancakes is bounded above by

$$2 + W(n) = 2 + (2n - 3) = 2(n+1) - 3.$$

In fact, this upper bound is attained on the stack of $n+1$ pancakes constructed as follows: flip a worst-case stack of n pancakes upside down and insert a pancake larger than all the others between the top and the next-to-the-top pancakes. (On the new stack, the algorithm will make two flips to reduce the problem to flipping the worst-case stack of n pancakes.) This completes the proof of the fact that

$$W(n+1) = 2(n+1) - 3,$$

which, in turn, completes our mathematical induction proof.

Note: The Web site mentioned in the problem's statement contains, in addition to a visualization applet, an interesting discussion of the problem. (Among other facts, it mentions that the only research paper published by Bill Gates was devoted to this problem.)

13. Compare the search number with the last element in the first row. If they match, stop. If the search number is smaller than the matrix element, the former can't be in the last column of the matrix, whose elements can be eliminated from the search. If the search number is larger than the last element in the first row, the former can't be in the first row of the matrix, whose elements can be eliminated from the search. Repeat this step for the smaller matrix until either a match is found or the remaining matrix shrinks to the empty one. Since on each iteration the algorithm eliminates one row or one column of the matrix from a further consideration, its time efficiency class is $O(n)$.

This file contains the exercises, hints, and solutions for Chapter 5 of the book "Introduction to the Design and Analysis of Algorithms," 3d edition, by A. Levitin. The problems that might be challenging for at least some students are marked by $\triangleright$; those that might be difficult for a majority of students are marked by $\blacktriangleright$.

Exercises 5.1

1. a. Write pseudocode for a divide-and-conquer algorithm for finding the position of the largest element in an array of n numbers.

   b. What will be your algorithm's output for arrays with several elements of the largest value?

   c. Set up and solve a recurrence relation for the number of key comparisons made by your algorithm.

   d. How does this algorithm compare with the brute-force algorithm for this problem?

2. a. Write pseudocode for a divide-and-conquer algorithm for finding values of both the largest and smallest elements in an array of n numbers.

   b. Set up and solve (for $n = 2^k$) a recurrence relation for the number of key comparisons made by your algorithm.

   c. How does this algorithm compare with the brute-force algorithm for this problem?

3. a. Write pseudocode for a divide-and-conquer algorithm for the exponentiation problem of computing a^n where n is a positive integer.

   b. Set up and solve a recurrence relation for the number of multiplications made by this algorithm.

   c. How does this algorithm compare with the brute-force algorithm for this problem?

4. As mentioned in Chapter 2, logarithm bases are irrelevant in most contexts arising in analyzing an algorithm's efficiency class. Is it true for both assertions of the Master Theorem that include logarithms?

5. Find the order of growth for solutions of the following recurrences.

   a. $T(n) = 4T(n/2) + n, \;\; T(1) = 1$

b. $T(n) = 4T(n/2) + n^2, \;\; T(1) = 1$

c. $T(n) = 4T(n/2) + n^3, \;\; T(1) = 1$

6. Apply mergesort to sort the list *E, X, A, M, P, L, E* in alphabetical order.

7. Is mergesort a stable sorting algorithm?

8. a. Solve the recurrence relation for the number of key comparisons made by mergesort in the worst case. (You may assume that $n = 2^k$.)

   b. Set up a recurrence relation for the number of key comparisons made by mergesort on best-case inputs and solve it for $n = 2^k$.

   c. Set up a recurrence relation for the number of key moves made by the version of mergesort given in Section 5.1. Does taking the number of key moves into account change the algorithm's efficiency class?

9. Let $A[0..n-1]$ be an array of n real numbers. A pair $(A[i], A[j])$ is said to be an ***inversion*** if these numbers are out of order, i.e., $i < j$ but $A[i] > A[j]$. Design an $O(n \log n)$ algorithm for counting the number of inversions.

10. One can implement mergesort without a recursion by starting with merging adjacent elements of a given array, then merging sorted pairs, and so on. Implement this bottom-up version of mergesort in the language of your choice.

11.

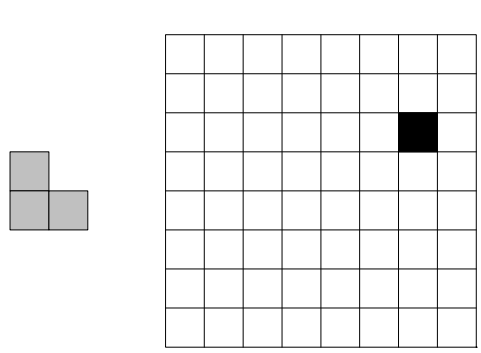

Tromino puzzle A tromino is an L-shaped tile formed by adjacent 1-by-1 squares. The problem is to cover any 2^n-by-2^n chessboard with one missing square (anywhere on the board) with trominoes. Trominoes should cover all the squares of the board except the missing one with no overlaps.

Design a divide-and-conquer algorithm for this problem.

Hints to Exercises 5.1

1. In more than one respect, this question is similar to the divide-and-conquer computation of the sum of n numbers.

2. Unlike Problem 1, a divide-and-conquer algorithm for this problem can be more efficient by a constant factor than the brute-force algorithm.

3. How would you compute a^8 by solving two exponentiation problems of size 4? How about a^9?

4. Look at the notations used in the theorem's statement.

5. Apply the Master Theorem.

6. Trace the algorithm as it was done for another input in the section.

7. How can mergesort reverse a relative ordering of two elements?

8. a. Use backward substitutions, as usual.

   b. What inputs minimize the number of key comparisons made by mergesort? How many comparisons are made by mergesort on such inputs during the merging stage?

   c. Do not forget to include key moves made both before the split and during the merging.

9. Modify mergesort to solve the problem.

10. n/a

11. A divide-and-conquer algorithm works by reducing a problem's instance to several smaller instances of the *same* problem.

Solutions to Exercises 5.1

1. a. Call **Algorithm** *MaxIndex*$(A, 0, n-1)$ where

Algorithm *MaxIndex*(A, l, r)
//Input: A portion of array $A[0..n-1]$ between indices l and r $(l \le r)$
//Output: The index of the largest element in $A[l..r]$
if $l = r$ **return** l
else $temp1 \leftarrow MaxIndex(A, l, \lfloor (l+r)/2 \rfloor)$
    $temp2 \leftarrow MaxIndex(A, \lfloor (l+r)/2 \rfloor + 1, r)$
    if $A[temp1] \ge A[temp2]$
        return $temp1$
    else return $temp2$

b. This algorithm returns the index of the leftmost largest element.

c. The recurrence for the number of element comparisons is

$$C(n) = C(\lceil n/2 \rceil) + C(\lfloor n/2 \rfloor) + 1 \quad \text{for } n > 1, \quad C(1) = 0.$$

Solving it by backward substitutions for $n = 2^k$ yields the following:

$$\begin{aligned}
C(2^k) &= 2C(2^{k-1}) + 1 \\
&= 2[2C(2^{k-2}) + 1] + 1 = 2^2 C(2^{k-2}) + 2 + 1 \\
&= 2^2[2C(2^{k-3}) + 1] + 2 + 1 = 2^3 C(2^{k-3}) + 2^2 + 2 + 1 \\
&= \ldots \\
&= 2^i C(2^{k-i}) + 2^{i-1} + 2^{i-2} + \cdots + 1 \\
&= \ldots \\
&= 2^k C(2^{k-k}) + 2^{k-1} + 2^{k-2} + \cdots + 1 = 2^k - 1 = n - 1.
\end{aligned}$$

We can verify that $C(n) = n - 1$ satisfies, in fact, the recurrence for every value of $n > 1$ by substituting it into the recurrence equation and considering separately the even $(n = 2i)$ and odd $(n = 2i + 1)$ cases. Let $n = 2i$, where $i > 0$. Then the left-hand side of the recurrence equation is $n - 1 = 2i - 1$. The right-hand side is

$$\begin{aligned}
C(\lceil n/2 \rceil) + C(\lfloor n/2 \rfloor) + 1 &= C(\lceil 2i/2 \rceil) + C(\lfloor 2i/2 \rfloor) + 1 \\
&= 2C(i) + 1 = 2(i-1) + 1 = 2i - 1,
\end{aligned}$$

which is the same as the left-hand side.

Let $n = 2i + 1$, where $i > 0$. Then the left-hand side of the recurrence equation is $n - 1 = 2i$. The right-hand side is

$$\begin{aligned}
C(\lceil n/2 \rceil) + C(\lfloor n/2 \rfloor) + 1 &= C(\lceil (2i+1)/2 \rceil) + C(\lfloor (2i+1)/2 \rfloor) + 1 \\
&= C(i+1) + C(i) + 1 = (i + 1 - 1) + (i - 1) + 1 = 2i,
\end{aligned}$$

which is the same as the left-hand side in this case, too.

d. A simple standard scan through the array in question requires the same number of key comparisons but avoids the overhead associated with recursive calls.

2. a. Call **Algorithm** *MinMax*$(A,\ 0,\ n-1,$ *minval, maxval*$)$ where

Algorithm *MinMax*$(A,\ l,\ r,$ *minval, maxval*$)$
//Finds the values of the smallest and largest elements in a given subarray
//Input: A portion of array $A[0..n-1]$ between indices l and r $(l \le r)$
//Output: The values of the smallest and largest elements in $A[l..r]$
//assigned to *minval* and *maxval,* respectively
if $r = l$
    minval $\leftarrow A[l]$; *maxval* $\leftarrow A[l]$
else if $r - l = 1$
        if $A[l] \le A[r]$
            minval $\leftarrow A[l]$; *maxval* $\leftarrow A[r]$
        else *minval* $\leftarrow A[r]$; *maxval* $\leftarrow A[l]$
else $//r - l > 1$
    MinMax$(A,\ l,\ \lfloor (l+r)/2 \rfloor,$ *minval, maxval*$)$
    MinMax$(A,\ \lfloor (l+r)/2 \rfloor + 1,\ r,$ *minval2, maxval2*$)$
    if *minval2* $<$ *minval*
        minval $\leftarrow$ *minval2*
    if *maxval2* $>$ *maxval*
        maxval $\leftarrow$ *maxval2*

b. Assuming for simplicity that $n = 2^k$, we obtain the following recurrence for the number of element comparisons $C(n)$:

$$C(n) = 2C(n/2) + 2 \ \text{ for } n > 2, \quad C(2) = 1, \quad C(1) = 0.$$

Solving it by backward substitutions for $n = 2^k$, $k \ge 1$, yields the following:

$$\begin{aligned}
C(2^k) &= 2C(2^{k-1}) + 2 \\
&= 2[2C(2^{k-2}) + 2] + 2 = 2^2 C(2^{k-2}) + 2^2 + 2 \\
&= 2^2[2C(2^{k-3}) + 2] + 2^2 + 2 = 2^3 C(2^{k-3}) + 2^3 + 2^2 + 2 \\
&= \ldots \\
&= 2^i C(2^{k-i}) + 2^i + 2^{i-1} + \cdots + 2 \\
&= \ldots \\
&= 2^{k-1} C(2) + 2^{k-1} + \cdots + 2 = 2^{k-1} + 2^k - 2 = \frac{3}{2}n - 2.
\end{aligned}$$

c. This algorithm makes about 25% fewer comparisons—$1.5n$ compared to $2n$—than the brute-force algorithm. (Note that if we didn't stop recursive calls when $n = 2$, we would've lost this gain.) In fact, the algorithm is

optimal in terms of the number of comparisons made. As a practical matter, however, it might not be faster than the brute-force algorithm because of the recursion-related overhead. (As noted in the solution to Problem 5 of Exercises 2.3, a nonrecursive scan of a given array that maintains the minimum and maximum values seen so far and updates them not for each element but for a pair of two consecutive elements makes the same number of comparisons as the divide-and-conquer algorithm but doesn't have the recursion's overhead.)

3. a. The following divide-and-conquer algorithm for computing a^n is based on the formula $a^n = a^{\lfloor n/2 \rfloor} a^{\lceil n/2 \rceil}$:

   Algorithm *DivConqPower*(a, n)
   //Computes a^n by a divide-and-conquer algorithm
   //Input: A number a and a positive integer n
   //Output: The value of a^n
   if $n = 1$ **return** a
   else return *DivConqPower*$(a, \lfloor n/2 \rfloor) *$ *DivConqPower*$(a, \lceil n/2 \rceil)$

   b. The recurrence for the number of multiplications is

   $$M(n) = M(\lfloor n/2 \rfloor) + M(\lceil n/2 \rceil) + 1 \quad \text{for } n > 1, \quad M(1) = 0.$$

   The solution to this recurrence (solved above for Problem 1) is $n - 1$.

   c. Though the algorithm makes the same number of multiplications as the brute-force method, it has to be considered inferior to the latter because of the recursion overhead.

4. For the second case, where the solution's class is indicated as $\Theta(n^d \log n)$, the logarithm's base could change the function by a constant multiple only and, hence, is irrelevant. For the third case, where the solution's class is $\Theta(n^{\log_b a})$, the logarithm is in the function's exponent and, hence, must be indicated since functions n^α have different orders of growth for different values of α.

5. The applications of the Master Theorem yield the following.

   a. $T(n) = 4T(n/2) + n$. Here, $a = 4$, $b = 2$, and $d = 1$. Since $a > b^d$, $T(n) \in \Theta(n^{\log_2 4}) = \Theta(n^2)$.

   b. $T(n) = 4T(n/2) + n^2$. Here, $a = 4$, $b = 2$, and $d = 2$. Since $a = b^d$, $T(n) \in \Theta(n^2 \log n)$.

c. $T(n) = 4T(n/2) + n^3$. Here, $a = 4$, $b = 2$, and $d = 3$. Since $a < b^d$, $T(n) \in \Theta(n^3)$.

6.

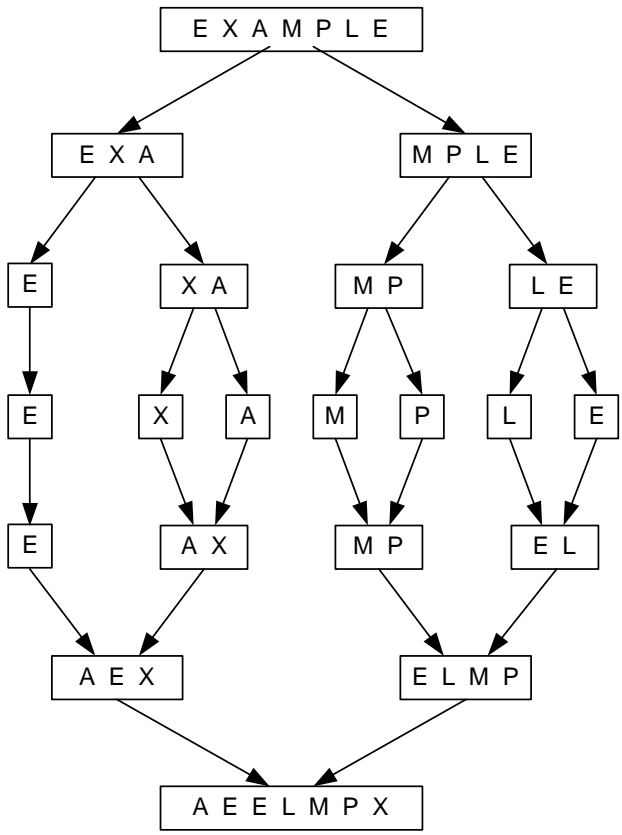

Here is a trace of mergesort applied to the input given:

7. Mergesort is stable, provided its implementation employs the comparison $\leq$ in merging. Indeed, assume that we have two elements of the same value in positions i and j, $i < j$, in a subarray before its two (sorted) halves are merged. If these two elements are in the same half of the subarray, their relative ordering will stay the same after the merging because the elements of the same half are processed by the merging operation in the FIFO fashion. Consider now the case when $A[i]$ is in the first half while $A[j]$ is in the second half. $A[j]$ is placed into the new array either after the first half becomes empty (and, hence, $A[i]$ has been already copied into the new array) or after being compared with some key $k > A[j]$ of the first half. In the latter case, since the first half is sorted before the merging

begins, $A[i] = A[j] < k$ cannot be among the unprocessed elements of the first half. Hence, by the time of this comparison, $A[i]$ has been already copied into the new array and therefore will precede $A[j]$ after the merging operation is completed.

8. a. The recurrence for the number of comparisons in the worst case, which was given in Section 5.1, is

$$C_w(n) = 2C_w(n/2) + n - 1 \quad \text{for } n > 1 \text{ (and } n = 2^k), \quad C_w(1) = 0.$$

Solving it by backward substitutions yields the following:

$$\begin{aligned}
C_w(2^k) &= 2C_w(2^{k-1}) + 2^k - 1 \\
&= 2[2C_w(2^{k-2}) + 2^{k-1} - 1] + 2^k - 1 = 2^2C_w(2^{k-2}) + 2 \cdot 2^k - 2 - 1 \\
&= 2^2[2C_w(2^{k-3}) + 2^{k-2} - 1] + 2 \cdot 2^k - 2 - 1 = 2^3C_w(2^{k-3}) + 3 \cdot 2^k - 2^2 - 2 - 1 \\
&= \ldots \\
&= 2^iC_w(2^{k-i}) + i2^k - 2^{i-1} - 2^{i-2} - \cdots - 1 \\
&= \ldots \\
&= 2^kC_w(2^{k-k}) + k2^k - 2^{k-1} - 2^{k-2} - \cdots - 1 = k2^k - (2^k - 1) = n \log n - n + 1.
\end{aligned}$$

b. The recurrence for the number of comparisons on best-case inputs (e.g.,

lists sorted in ascending or descending order) is

$$C_b(n) = 2C_b(n/2) + n/2 \quad \text{for } n > 1 \text{ (and } n = 2^k), \quad C_b(1) = 0.$$

Thus,

$$\begin{aligned}
C_b(2^k) &= 2C_b(2^{k-1}) + 2^{k-1} \\
&= 2[2C_b(2^{k-2}) + 2^{k-2}] + 2^{k-1} = 2^2C_b(2^{k-2}) + 2^{k-1} + 2^{k-1} \\
&= 2^2[2C_b(2^{k-3}) + 2^{k-3}] + 2^{k-1} + 2^{k-1} = 2^3C_b(2^{k-3}) + 2^{k-1} + 2^{k-1} + 2^{k-1} \\
&= \ldots \\
&= 2^iC_b(2^{k-i}) + i2^{k-1} \\
&= \ldots \\
&= 2^kC_b(2^{k-k}) + k2^{k-1} = k2^{k-1} = \frac{1}{2}n \log n.
\end{aligned}$$

c. If $n > 1$, the algorithm copies $\lfloor n/2 \rfloor + \lceil n/2 \rceil = n$ elements first and then makes n more moves during the merging stage. This yields the following recurrence for the number of moves $M(n)$:

$$M(n) = 2M(n/2) + 2n \quad \text{for } n > 1, \quad M(1) = 0.$$

According to the Master Theorem, its solution is in $\Theta(n \log n)$—the same class established by the analysis of the number of key comparisons only.

5. Let *ModifiedMergesort* be a mergesort modified to return the number of inversions in its input array $A[0..n-1]$ in addition to sorting it. Obviously, for an array of size 1, *ModifiedMergesort*$(A[0])$ should return 0. Let i_{left} and i_{right} be the number of inversions returned by *ModifiedMergesort*$(A[0..mid-1])$ and *ModifiedMergesort*$(A[mid..n-1])$, respectively, where mid is the index of the middle element in the input array $A[0..n-1]$. The total number of inversions in $A[0..n-1]$ can then be computed as $i_{left} + i_{right} + i_{merge}$, where i_{merge}, the number of inversions involving elements from both halves of $A[0..n-1]$, is computed during the merging as follows. Let $A[i]$ and $A[j]$ be two elements from the left and right half of $A[0..n-1]$, respectively, that are compared during the merging. If $A[i] \leq A[j]$, we output $A[i]$ to the sorted list without incrementing i_{merge} because $A[i]$ cannot be a part of an inversion with any of the remaining elements in the second half, which are greater than or equal to $A[j]$. If, on the other hand, $A[i] > A[j]$, we output $A[j]$ and increment i_{merge} by $mid - i$, the number of remaining elements in the first half, because all those elements (and only they) form an inversion with $A[j]$.

10. n/a

11.

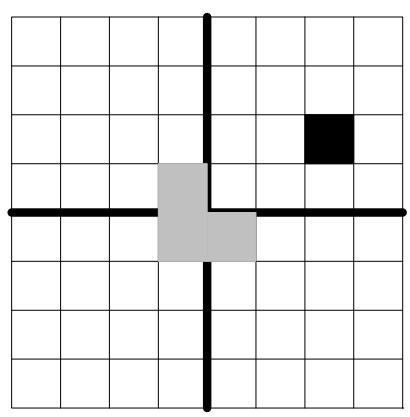

If $n = 1$, each of the four possible 2×2 boards with a missing square can be covered in the obvious fashion by a single L-tromino. For $n > 1$, we can always place one L-tromino at the center of the $2^n \times 2^n$ chessboard with one missing square to reduce the problem to four subproblems of tiling $2^{n-1} \times 2^{n-1}$ boards, each with one missing square too. This L-tromino should cover three of the four central squares that are not in the quarter of the board with the missing square. An example is shown below.

Then each of the four smaller problems can be solved recursively until a trivial case of a 2×2 board with a missing square is reached.

Exercises 5.2

1. Apply quicksort to sort the list E, X, A, M, P, L, E in alphabetical order.

   Draw the tree of the recursive calls made.in alphabetical order. Draw the

   tree of the recursive calls made.

2. For the partitioning procedure outlined in this section:

   a. Prove that if the scanning indices stop while pointing to the same element, i.e., $i = j$, the value they are pointing to must be equal to p.

   b. Prove that when the scanning indices stop, j cannot point to an element more than one position to the left of the one pointed to by i.

3. Is quicksort a stable sorting algorithm?

4. Give an example of an array of n elements for which the sentinel mentioned in the text is actually needed. What should be its value? Also explain why a single sentinel suffices for any input.

5. For the version of quicksort given in this section:

   a. Are arrays made up of all equal elements the worst-case input, the best-case input, or neither?

   b. Are strictly decreasing arrays the worst-case input, the best-case input, or neither?

6. a. For quicksort with the median-of-three pivot selection, are strictly increasing arrays the worst-case input, the best-case input, or neither?

   b. Answer the same question for strictly decreasing arrays.

7. a. Estimate how many times faster quicksort will sort an array of one million random numbers than insertion sort.

   b. True or false: For every $n > 1$, there are n-element arrays that are sorted faster by insertion sort than by quicksort?

8. Design an algorithm to rearrange elements of a given array of n real numbers so that all its negative elements precede all its positive elements. Your algorithm should be both time efficient and space efficient.

9. ► The ***Dutch national flag problem*** is to rearrange an array of characters R, W, and B (red, white, and blue are the colors of the Dutch national flag) so that all the R's come first, the W's come next, and the B's come last. Design a linear in-place algorithm for this problem.

10. Implement quicksort in the language of your choice. Run your program on a sample of inputs to verify the theoretical assertions about the algorithm's efficiency.

11. ▶ *Nuts and bolts* You are given a collection of n bolts of different widths and n corresponding nuts. You are allowed to try a nut and bolt together, from which you can determine whether the nut is larger than the bolt, smaller than the bolt, or matches the bolt exactly. However, there is no way to compare two nuts together or two bolts together. The problem is to match each bolt to its nut. Design an algorithm for this problem with average-case efficiency in $\Theta(n \log n)$. [Raw91]

Hints to Exercises 5.2

1. We traced the algorithm on another instance in the section.
2. Use the rules for stopping the scans.
3. The definition of stability of a sorting algorithm was given in Section 1.3. Your example does not have to be large.
4. Trace the algorithm to see on which inputs index i gets out of bounds.
5. Study what the section's version of quicksort does on such arrays. You should base your answers on the number of key comparisons, of course.
6. Where will splits occur on the inputs in question?
7. a. Computing the ratio $n^2/(n \log_2 n)$ for $n = 10^6$ is incorrect.

   b. Think the best-case and worst-case inputs.
8. Use the partition idea.
9. a. You may want to solve first the two-color flag problem, i.e., rearrange efficiently an array of R's and B's. (A similar problem is Problem 8 in this section's exercises.)

   b. Extend the definition of a partition.
10. n/a
11. Use the partition idea.

Solutions to Exercises 5.2

1.

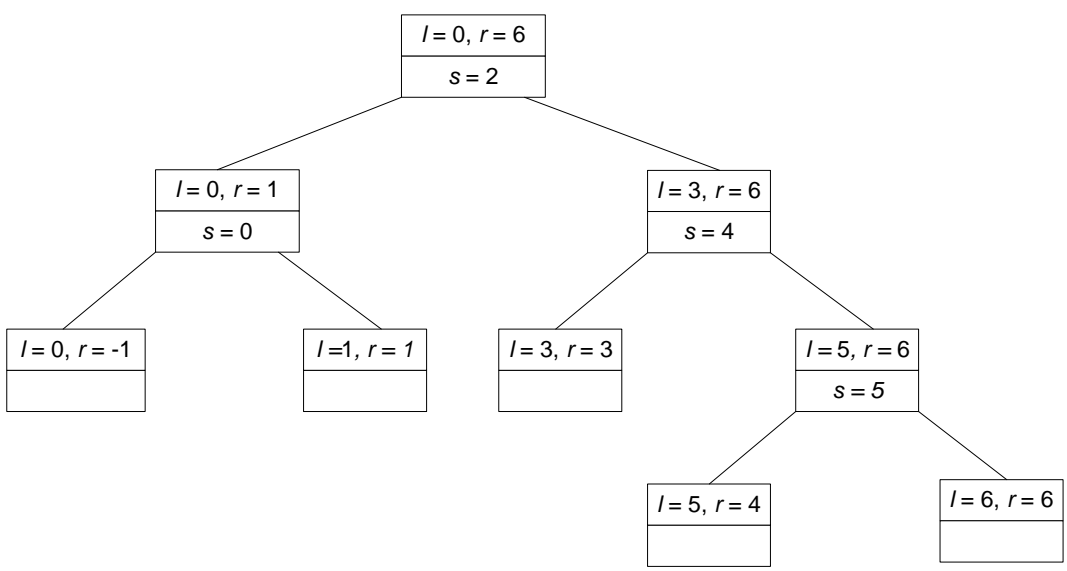

Applying the version of quicksort given in Section 5.2, we get the following:

0	1	2	3	4	5	6
	^{i}					^{j}
E	X	A	M	P	L	E
		^{j}	^{i}			
E	E	A	M	P	L	X
A	E	**E**	M	P	L	X
	$^{i\ j}$					
A	E					
^{j}	^{i}					
A	E					
A	E					
	E					

				^{i}		^{j}
			M	P	L	X
				^{i}	^{j}	
			M	P	L	X
				^{i}	^{j}	
			M	L	P	X
				^{j}	^{i}	
			M	L	P	X
			L	**M**	P	X
			L			

						$^{i\ j}$
					P	X
					^{j}	^{i}
					P	X
					P	X
						X

2. a. Let $i = j$ be the coinciding values of the scanning indices. According to the rules for stopping the i (left-to-right) and j (right-to-left) scans, $A[i] \geq p$ and $A[j] \leq p$ where p is the pivot's value. Hence, $A[i] = A[j] = p$.

   b. Let i be the value of the left-to-right scanning index after it stopped. Since $A[i-1] \leq p$, the right-to-left scanning index will have to stop no later than reaching $i - 1$.

3. Consider how quicksort works on a two-element array of equal values $v_1 = v_2$:

$$\begin{array}{cc} 0 & 1 \\ & ij \\ \mathbf{v}_1 & v_2 \\ v_2 & \mathbf{v}_1 \end{array}$$

4. With the pivot being the leftmost element, the left-to-right scan will get out of bounds if and only if the pivot is larger than all the other elements. Appending a sentinel of value equal $A[0]$ (or larger than $A[0]$) after the array's last element will stop the index of the left-to-right scan of $A[0..n-1]$ from going beyond position n. A single sentinel will suffice by the following reason. In quicksort, when $Partition(A[l..r])$ is called for $r < n - 1$, all the elements to the right of position r are greater than or equal to all the elements in $A[l..r]$. Hence, $A[r + 1]$ will automatically play the role of a sentinel to stop index i from going beyond position $r + 1$.

5. a. Arrays composed of all equal elements constitute the best case because all the splits will happen in the middle of corresponding subarrays.

   b. Strictly decreasing arrays constitute the worst case because all the splits will yield one empty subarray. (Note that we need to show this to be the case on two consecutive iterations of the algorithm because the first iteration does not yield a decreasing array of size $n - 1$.)

6. The best case for both questions. For either a strictly increasing or strictly decreasing subarray, the median of the first, last, and middle values will be the median of the entire subarray. Using it as a pivot will split the subarray in the middle. This will cause the total number of key comparisons be the smallest.

7. a. The average case estimations for the number of comparisons made by quicksort and insertion sort are $2n \ln n$ and $n^2/4$, respectively. Hence,

$$\frac{T_{insert}(10^6)}{T_{quick}(10^6)} \approx \frac{c(10^6)^2/4}{c10^6 \ln 10^6} \approx 18,000.$$

b. On strictly increasing arrays of n elements, insertion sort makes $n-1$ comparisons while they are worst-case inputs for quicksort requiring $(n+1)(n+2)/2-3$ comparisons. Even with the median-of-three pivot selection, quicksort will make $n+1$ comparisons before the first partitioning of the array.

8. The following algorithm uses the partition idea similar to that of quicksort, although it's implemented somewhat differently. Namely, on each iteration the algorithm maintains three sections (possibly empty) in a given array: all the elements in $A[0..i-1]$ are negative, all the elements in $A[i..j]$ are unknown, and all the elements in $A[j+1..n]$ are nonnegative:

$A[0]$	...	$A[i-1]$	$A[i]$	...	$A[j]$	$A[j+1]$	...	$A[n-1]$
all are < 0			unknown			all are ≥ 0		

On each iteration, the algorithm shrinks the size of the unknown section by one element either from the left or from the right.

Algorithm *NegBeforePos*$(A[0..n-1])$
//Puts negative elements before positive (and zeros, if any) in an array
//Input: Array $A[0.\ n-1]$ of real numbers
//Output: Array $A[0.\ n-1]$ in which all its negative elements precede nonnegative
$i \leftarrow 0$; $j \leftarrow n-1$
while $i \leq j$ **do** //$i < j$ would suffice
  if $A[i] < 0$ //shrink the unknown section from the left
    $i \leftarrow i+1$
  else //shrink the unknown section from the right
    swap$(A[i], A[j])$
    $j \leftarrow j-1$

Note: If we want all the zero elements placed after all the negative elements but before all the positive ones, the problem becomes the Dutch flag problem (see Problem 9 in these exercises).

9. The following algorithm uses the partition idea similar to that of quicksort. (See also a simpler 2-color version of this problem in Problem 8 in these exercises.) On each iteration, the algorithm maintains four sections (possibly empty) in a given array: all the elements in $A[0..r-1]$ are filled with R's, all the elements in $A[r..w-1]$ are filled with W's, all the elements in $A[w..b]$ are unknown, and all the elements in $A[b+1..n-1]$ are filled with B's.

$A[0]$	...	$A[r-1]$	$A[r]$	...	$A[w-1]$	$A[w]$	...	$A[b]$	$A[b+1]$	...	$A[n-1]$
all are filled with R's			all are filled with W's			unknown			all are filled with B's		

On each iteration, the algorithm shrinks the size of the unknown section by one element either from the left or from the right.

Algorithm *DutchFlag*($A[0..n-1]$)
//Sorts an array with values in a three-element set
//Input: An array $A[0..n-1]$ of characters from {'R', 'W', 'B'}
//Output: Array $A[0..n-1]$ in which all its R elements precede
// all its W elements that precede all its B elements
$r \leftarrow 0$; $w \leftarrow 0$; $b \leftarrow n-1$
while $w \leq b$ **do**
  if $A[w]$ = 'R'
    swap($A[r], A[w]$); $r \leftarrow r+1$; $w \leftarrow w+1$
  else if $A[w]$ = 'W'
    $w \leftarrow w+1$
  else //$A[w]$ = 'B'
    swap($A[w], A[b]$); $b \leftarrow b-1$

b. One can partition an array in three subarrays—the elements that are smaller than the pivot, the elements that are equal to the pivot, and the elements that are greater than the pivot—and then sort the first and last subarrays recursively.

10. n/a

11. Randomly select a nut and try each of the bolts for it to find the matching bolt and separate the bolts that are smaller and larger than the selected nut into two disjoint sets. Then try each of the unmatched nuts against the matched bolt to separate those that are larger from those that are smaller than the bolt. As a result, we've identified a matching pair and partitioned the remaining nuts and bolts into two smaller independent instances of the same problem. The average number of nut-bolt comparisons $C(n)$ is defined by the recurrence very similar to the one for quicksort in Section 5.2:

$$C(n) = \frac{1}{n}\sum_{s=0}^{n-1}[(2n-1) + C(s) + C(n-1-s)], \quad C(1) = 0,\ C(0) = 0.$$

The solution to this recurrence can be shown to be in $\Theta(n \log n)$, similar to the solution for the average number of comparisons made by quicksort.

Note: See a $O(n \log n)$ deterministic algorithm for this problem in the paper by Janos Komlos, Yuan Ma and Endre Szemeredi "Matching Nuts and Bolts in O(nlogn) Time," SIAM J. Discrete Math. 11, No.3, 347-372 (1998).

Exercises 5.3

1. Design a divide-and-conquer algorithm for computing the number of levels in a binary tree. (In particular, the algorithm must return 0 and 1 for the empty and single-node trees, respectively.) What is the time efficiency class of your algorithm?

2. The following algorithm seeks to compute the number of leaves in a binary tree.

   Algorithm *LeafCounter(T)*
   //Computes recursively the number of leaves in a binary tree
   //Input: A binary tree T
   //Output: The number of leaves in T
   if $T = \varnothing$ **return** 0
   else return *LeafCounter*(T_{left})+ *LeafCounter*(T_{right})

   Is this algorithm correct? If it is, prove it; if it is not, make an appropriate correction.

3. Can you compute the height of a binary tree with the same assympotic efficiency as the section's divide-and-conquer algorithm but without using a stack explicitly or implicitly? Of course, you may use a different algorithm althogether.

4. Prove equality (5.2) by mathematical induction.

5.

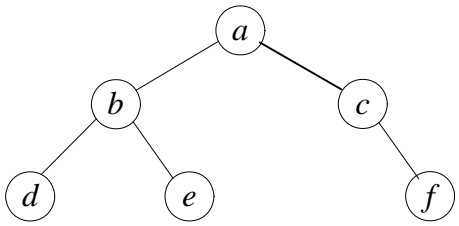

Traverse the following binary tree
   a. in preorder.
   b. in inorder.
   c. in postorder.

6. Write pseudocode for one of the classic traversal algorithms (preorder, inorder, and postorder) for binary trees. Assuming that your algorithm is recursive, find the number of recursive calls made.

7. Which of the three classic traversal algorithms yields a sorted list if applied to a binary search tree? Prove this property.

8. a. Draw a binary tree with 10 nodes labeled 0, 1, ..., 9 in such a way that the inorder and postorder traversals of the tree yield the following lists: 9, 3, 1, 0, 4, 2, 7, 6, 8, 5 (inorder) and 9, 1, 4, 0, 3, 6, 7, 5, 8, 2 (postorder).

   b. Give an example of two permutations of the same n labels $0, 1, .., n-1$ that cannot be inorder and postorder traversal lists of the same binary tree.

   c. Design an algorithm that constructs a binary tree for which two given lists of n labels $0, 1, .., n-1$ are generated by the inorder and postorder traversals of the tree. Your algorithm should also identify inputs for which the problem has no solution.

9. The ***internal path length*** I of an extended binary tree is defined as the sum of the lengths of the paths—taken over all internal nodes—from the root to each internal node. Similarly, the ***external path length*** E of an extended binary tree is defined as the sum of the lengths of the paths—taken over all external nodes—from the root to each external node. Prove that $E = I + 2n$ where n is the number of internal nodes in the tree.

10. Write a program for computing the internal path length of an extended binary tree. Use it to investigate empirically the average number of key comparisons for searching in a randomly generated binary search tree.

11. *Chocolate bar puzzle* Given an n-by-m chocolate bar, you need to break it into nm 1-by-1 pieces. You can break a bar only in a straight line, and only one bar can be broken at a time. Design an algorithm that solves the problem with the minimum number of bar breaks. What is this minimum number? Justify your answer by using properties of a binary tree.

Hints to Exercises 5.3

1. The problem is almost identical to the one discussed in the section.
2. Trace the algorithm on a small input.
3. This can be done by an algorithm discussed in an earlier chapter of the book.
4. Use strong induction on the number of internal nodes.
5. This is a standard exercise that you have probably done in your data structures course. With the traversal definitions given at the end of the section, you should be able to trace them even if you have never encountered these algorithms before.
6. Your pseudocode can simply mirror the traversal definition.
7. If you do not know the answer to this important question, you may want to check the results of the traversals on a small binary search tree. For a proof, answer this question: What can be said about two nodes with keys k_1 and k_2 if $k_1 < k_2$?
8. Find the root's label of the binary tree first, and then identify the labels of the nodes in its left and right subtrees.
9. Use strong induction on the number of internal nodes.
10. n/a
11. Breaking the chocolate bar can be represented by a binary tree.

Solutions to Exercises 5.3

1. **Algorithm** *Levels*(T)
   //Computes recursively the number of levels in a binary tree
   //Input: Binary tree T
   //Output: Number of levels in T
   if $T = \varnothing$ **return** 0
   else return $\max\{\mathit{Levels}(T_L), \mathit{Levels}(T_R)\} + 1$

   This is a $\Theta(n)$ algorithm, by the same reason *Height*(T) discussed in the section is.

2. The algorithm is incorrect because it returns 0 for any binary tree; in particular, it returns 0 instead of 1 for the one-node binary tree. Here is a corrected version:

   Algorithm *LeafCounter*(T)
   //Computes recursively the number of leaves in a binary tree
   //Input: A binary tree T
   //Output: The number of leaves in T
   if $T = \varnothing$ **return** 0 //empty tree
   else if $T_L = \varnothing$ **and** $T_R = \varnothing$ **return** 1 //one-node tree
   else return *LeafCounter*(T_L)+ *LeafCounter*(T_R) //general case

3. Starting at the root, traverse the binary tree by breadth-first search to find the level of each node. The largest of these numbers is, by the definition, the height of the tree.

4. Here is a proof of equality (5.2) by strong induction on the number of internal nodes $n \geq 0$. The basis step is true because for $n = 0$ we have the empty tree whose extended tree has 1 external node by definition. For the inductive step, let us assume that

   $$x = k + 1$$

   for any extended binary tree with $0 \leq k < n$ internal nodes. Let T be a binary tree with n internal nodes and let n_L and x_L be the numbers of internal and external nodes in the left subtree of T, respectively, and let n_R and x_R be the numbers of internal and external nodes in the right subtree of T, respectively. Since $n > 0$, T has a root, which is its internal node, and hence

   $$n = n_L + n_R + 1.$$

   Since both $n_L < n$ and $n_R < n$, we can use equality (4.5), assumed to be correct for the left and right subtree of T, to obtain the following:

   $$x = x_L + x_R = (n_L + 1) + (n_R + 1) = (n_L + n_R + 1) + 1 = n + 1,$$

which completes the proof.

5. a. Preorder: $a \quad b \quad d \quad e \quad c \quad f$

   b. Inorder: $d \quad b \quad e \quad a \quad c \quad f$

   c. Postorder: $d \quad e \quad b \quad f \quad c \quad a$

6. Here is pseudocode of the preorder traversal:

   Algorithm *Preorder*(T)
   //Implements the preorder traversal of a binary tree
   //Input: Binary tree T (with labeled vertices)
   //Output: Node labels listed in preorder
   if $T \neq \varnothing$
   print label of T's root
   Preorder(T_L) //T_L is the root's left subtree
   Preorder(T_R) //T_R is the root's right subtree

   The number of calls, $C(n)$, made by the algorithm is equal to the number of nodes, both internal and external, in the extended tree. Hence, according to the formula in the section,

$$C(n) = 2n + 1.$$

7. The inorder traversal yields a sorted list of keys of a binary search tree. In order to prove it, we need to show that if $k_1 < k_2$ are two keys in a binary search tree then the inorder traversal visits the node containing k_1 before the node containing k_2. Let k_3 be the key at their nearest common ancestor. (Such a node is uniquely defined for any pair of nodes in a binary tree. If one of the two nodes at hand is an ancestor of the other, their nearest common ancestor coincides with the ancestor.) If the k_3's node differ from both k_1's node and k_2's node, the definition of a binary search tree implies that k_1 and k_2 are in the left and right subtrees of k_3, respectively. If k_3's node coincides with k_2's node (k_1's node), k_1's node (k_2's node) is in the left (right) subtree rooted at k_2's node (k_1's node). In each of these cases, the inorder traversal visits k_1's node before k_2's node.

8. a.

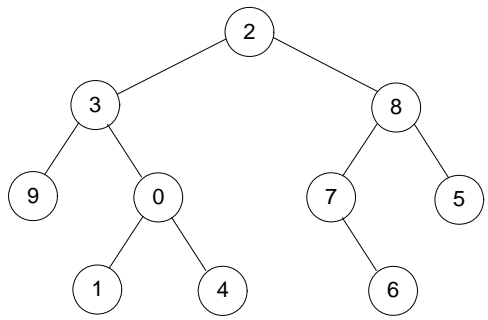

The root's label is listed last in the postorder tree: hence, it is 2. The labels preceding 2 in the order list—9,3,1,0,4—form the inorder traversal list of the left subtree; the corresponding postorder list for the left subtree traversal is given by the first four labels of the postorder list: 9,1,4,0,3.

Similarly, for the right subtree, the inorder and postorder lists are, respectively, 7,6,8,5 and 6,7,5,8. Applying the same logic recursively to each of the subtrees yields the following binary tree:

b. There is no such example for $n = 2$. For $n = 3$, lists 0,1,2 (inorder) and 2,0,1 (postorder) provide one.

c. The problem can be solved by a recursive algorithm based on the following observation: There exists a binary tree with inorder traversal list $i_0, i_1, ..., i_{n-1}$ and postorder traversal list $p_0, p_1, ..., p_{n-1}$ if and only if $p_{n-1} = i_k$ (the root's label), the sets formed by the first k labels in both lists are the same: $\{i_0, i_1, ..., i_{k-1}\} = \{p_0, p_1, ..., p_{k-1}\}$ (the labels of the nodes in the left subtree) and the sets formed by the other $n - k - 1$ labels excluding the root are the same: $\{i_{k+1}, i_{k+2}, ..., i_{n-1}\} = \{p_k, p_{k+1}, ..., p_{n-2}\}$ (the labels of the nodes in the right subtree).

Algorithm *Tree*$(i_0, i_1, ..., i_{n-1},\ p_0, p_1, ..., p_{n-1})$
//Construct recursively the binary tree based on the inorder and postorder traversal lists
//Input: Lists $i_0, i_1, ..., i_{n-1}$ and $p_0, p_1, ..., p_{n-1}$ of inorder and postorder traversals, respectively
//Output: Binary tree T, specified in preorder, whose inorder and postorder traversals yield the lists given or -1 if such a tree doesn't exist
Find element i_k in the inorder list that is equal to the last element p_{n-1} of the postorder list.
if the previous search was unsuccessful **return** -1
else *print*(i_k)
Tree$(i_0, i_1, ..., i_{k-1},\ p_0, p_1, ..., p_{k-1})$
Tree$(i_{k+1}, i_{k+2}, ..., i_{n-1},\ p_k, p_{k+1}, ..., p_{n-2})$

9. We can prove equality $E = I + 2n$, where E and I are, respectively,. the external and internal path lengths in an extended binary tree with n internal nodes by induction on n. The basis case, for $n = 0$, holds because

both E and I are equal to 0 in the extended tree of the empty binary tree. For the general case of induction, we assume that

$$E = I + 2k$$

for any extended binary tree with $0 \leq k < n$ internal nodes. To prove the equality for an extended binary tree T with n internal nodes, we are going to use this equality for T_L and T_R, the left and right subtrees of T. (Since $n > 0$, the root of the tree is an internal node, and hence the number of internal nodes in both the left and right subtree is less than n.) Thus,

$$E_L = I_L + 2n_L,$$

where E_L and I_L are external and internal paths, respectively, in the left subtree T_L, which has n_L internal and x_L external nodes, respectively. Similarly,

$$E_R = I_R + 2n_R,$$

where E_R and I_R are external and internal paths, respectively, in the right subtree T_R, which has n_R internal and x_R external nodes, respectively. Since the length of the simple path from the root of $T_L(T_R)$ to a node in $T_L(T_R)$ is one less than the length of the simple path from the root of T to that node, we have

$$\begin{aligned} E &= (E_L + x_L) + (E_R + x_R) \\ &= (I_L + 2n_L + x_L) + (I_R + 2n_R + x_R) \\ &= [(I_L + n_L) + (I_R + n_R)] + (n_L + n_R) + (x_L + x_R) \\ &= I + (n-1) + x, \end{aligned}$$

where x is the number of external nodes in T. Since $x = n+1$ (see Section 5.3), we finally obtain the desired equality:

$$E = I + (n-1) + x = I + 2n.$$

10. n/a

11. We can represent operations of any algorithm solving the problem by a full binary tree in which parental nodes represent breakable pieces and leaves represent 1×1 pieces of the original bar. The number of the latter is nm; and the number of the former, which is equal to the number of the bar breaks, is one less, i.e., $nm - 1$, according to equation (5.2) in Section 5.3. (Note: This elegant solution was suggested to the author by Simon Berkovich, one of the book's reviewers.)

    Alternatively, we can reason as follows: Since only one bar can be broken

at a time, any break increases the number of pieces by 1. Hence, $nm - 1$ breaks are needed to get from a single $n \times m$ piece to nm 1×1 pieces, which is obtained by *any* sequence of $nm - 1$ allowed breaks. (The same argument can be made more formally by mathematical induction.)

Exercises 5.4

1. What are the smallest and largest numbers of digits the product of two decimal n-digit integers can have?

2. Compute $2101 * 1130$ by applying the divide-and-conquer algorithm outlined in the text.

3. a. Prove the equality $a^{\log_b c} = c^{\log_b a}$, which was used twice in Section 5.4.

   b. Why is $n^{\log_2 3}$ better than $3^{\log_2 n}$ as a closed-form formula for $M(n)$?

4. a. Why did we not include multiplications by 10^n in the multiplication count $M(n)$ of the large-integer multiplication algorithm?

   b. In addition to assuming that n is a power of 2, we made, for the sake of simplicity, another, more subtle, assumption in setting up a recurrence relation for $M(n)$ which is not always true (it does not change the final answer, however.) What is this assumption?

5. How many one-digit additions are made by the pen-and-pencil algorithm in multiplying two n-digit integers? (You may disregard potential carries.)

6. Verify the formulas underlying Strassen's algorithm for multiplying 2-by-2 matrices.

7. Apply Strassen's algorithm to compute

$$\begin{bmatrix} 1 & 0 & 2 & 1 \\ 4 & 1 & 1 & 0 \\ 0 & 1 & 3 & 0 \\ 5 & 0 & 2 & 1 \end{bmatrix} * \begin{bmatrix} 0 & 1 & 0 & 1 \\ 2 & 1 & 0 & 4 \\ 2 & 0 & 1 & 1 \\ 1 & 3 & 5 & 0 \end{bmatrix}$$

   exiting the recursion when $n = 2$, i.e., computing the products of 2-by-2 matrices by the brute-force algorithm.

8. Solve the recurrence for the number of additions required by Strassen's algorithm. (Assume that n is a power of 2.)

9. V. Pan [Pan78] has discovered a divide-and-conquer matrix multiplication algorithm that is based on multiplying two 70-by-70 matrices using 143,640 multiplications. Find the asymptotic efficiency of Pan's algorithm (you can ignore additions) and compare it with that of Strassen's algorithm.

10. Practical implementations of Strassen's algorithm usually switch to the brute-force method after matrix sizes become smaller than some "crossover point". Run an experiment to determine such crossover point on your computer system.

Hints to Exercises 5.4

1. You might want to answer the question for $n = 2$ first and then generalize it.

2. Trace the algorithm on the input given. You will have to use it again in order to compute the products of two-digit numbers as well.

3. a. Take logarithms of both sides of the equality.

   b What did we use the closed-form formula for?

4. a. How do we multiply by powers of 10?

   b. Try to repeat the argument for, say, $98 * 76$.

5. Counting the number of one-digit additions made by the pen-and-pencil algorithm in multiplying, say, two four-digit numbers, should help answering the general question.

6. Check the formulas by simple algebraic manipulations.

7. Trace Strassen's algorithm on the input given. (It takes some work, but it would have been much more of it if you were asked to stop the recursion when $n = 1$.) It is a good idea to check your answer by multiplying the matrices by the brute-force (i.e., definition-based) algorithm, too.

8. Use the method of backward substitutions to solve the recurrence given in the text.

9. The recurrence for the number of multiplications in Pan's algorithm is similar to that for Strassen's algorithm. Use the Master Theorem to find the order of growth of its solution.

10. n/a

Solutions to Exercises 5.4

1. The smallest decimal n-digit positive integer is $1\underbrace{0...0}_{n-1}$, i. e., 10^{n-1}. The product of two such numbers is $10^{n-1} \cdot 10^{n-1} = 10^{2n-2}$, which has $2n-1$ digits (1 followed by $2n-2$ zeros).

   The largest decimal n-digit integer is $\underbrace{9...9}_{n}$, i.e., $10^n - 1$. The product of two such numbers is $(10^n-1)(10^n-1) = 10^{2n} - 2 \cdot 10^n + 1$, which has $2n$ digits (because 10^{2n-1} and $10^{2n}-1$ are the smallest and largest numbers with $2n$ digits, respectively, and $10^{2n} - 1 < 10^{2n} - 2 \cdot 10^n + 1 < 10^{2n} - 1$).

2. For $2101 * 1130$:

$$\begin{aligned} c_2 &= 21 * 11 \\ c_0 &= 01 * 30 \\ c_1 &= (21+01) * (11+30) - (c_2 + c_0) = 22 * 41 - 21 * 11 - 01 * 30. \end{aligned}$$

   For $21 * 11$:

$$\begin{aligned} c_2 &= 2 * 1 = 2 \\ c_0 &= 1 * 1 = 1 \\ c_1 &= (2+1) * (1+1) - (2+1) = 3 * 2 - 3 = 3. \\ \text{So, } 21 * 11 &= 2 \cdot 10^2 + 3 \cdot 10^1 + 1 = 231. \end{aligned}$$

   For $01 * 30$:

$$\begin{aligned} c_2 &= 0 * 3 = 0 \\ c_0 &= 1 * 0 = 0 \\ c_1 &= (0+1) * (3+0) - (0+0) = 1 * 3 - 0 = 3. \\ \text{So, } 01 * 30 &= 0 \cdot 10^2 + 3 \cdot 10^1 + 0 = 30. \end{aligned}$$

   For $22 * 41$:

$$\begin{aligned} c_2 &= 2 * 4 = 8 \\ c_0 &= 2 * 1 = 2 \\ c_1 &= (2+2) * (4+1) - (8+2) = 4 * 5 - 10 = 10. \\ \text{So, } 22 * 41 &= 8 \cdot 10^2 + 10 \cdot 10^1 + 2 = 902. \end{aligned}$$

   Hence

$$2101 * 1130 = 231 \cdot 10^4 + (902 - 231 - 30) \cdot 10^2 + 30 = 2,374,130.$$

3. a. Taking the base-b logarithms of both hand sides of the equality $a^{\log_b c} = c^{\log_b a}$ yields $\log_b c \log_b a = \log_b a \log_b c$. Since two numbers are equal if and only if their logarithms to the same base are equal, the equality in question is proved.

   b. It is easier to compare $n^{\log_2 3}$ with n^2 (the number of digit multiplications made by the classic algorithm) than $3^{\log_2 n}$ with n^2.

4. a. When working with decimal integers, multiplication by a power of 10 can be done by a shift.

   b. In the formula for c_1, the sum of two $n/2$-digit integers can have not $n/2$ digits, as it was assumed, but $n/2+1$.

5. Let a and b be two n-digit integers such that the product of each pair of their digits is a one-digit number. Then the result of the pen-and-pencil algorithm will look as follows:

$$
\begin{array}{lcccccccc}
a: & & & & & a_{n-1} & \dots & a_1 & a_0 \\
b: & & & & & b_{n-1} & \dots & b_1 & b_0 \\
\hline
 & & & & & d_{n-1,0} & \dots & d_{1,0} & d_{0,0} \\
 & & & & d_{n-1,1} & d_{n-2,1} & & d_{0,1} & \\
 & & d_{n-2,n-1} & \dots & & & & & \\
 & d_{n-1,n-1} & d_{n-2,n-1} & \dots & d_{1,n-1} & d_{0,n-1} & & & \\
\hline
\#\text{ additions} & 0 & 1 & \dots & n-2 & n-1 & \dots & 1 & 0
\end{array}
$$

   Hence, the total number of additions without carries will be

$$
\begin{aligned}
& 1+2+\dots+(n-1)+(n-2)+\dots+1 \\
= \; & [1+2+\dots+(n-1)]+[(n-2)+\dots+1] \\
= \; & \frac{(n-1)n}{2}+\frac{(n-2)(n-1)}{2} = (n-1)^2.
\end{aligned}
$$

6. $m_1+m_4-m_5+m_7 =$
   $(a_{00}+a_{11})(b_{00}+b_{11})+a_{11}(b_{10}-b_{00})-(a_{00}+a_{01})b_{11}+(a_{01}-a_{11})(b_{10}+b_{11}) =$
   $a_{00}b_{00}+a_{11}b_{00}+a_{00}b_{11}+a_{11}b_{11}+a_{11}b_{10}-a_{11}b_{00}-a_{00}b_{11}-a_{01}b_{11}+a_{01}b_{10}-$
   $a_{11}b_{10}+a_{01}b_{11}-a_{11}b_{11}$
   $= a_{00}b_{00}+a_{01}b_{10}$

   $m_3+m_5 = a_{00}(b_{01}-b_{11})+(a_{00}+a_{01})b_{11} = a_{00}b_{01}-a_{00}b_{11}+a_{00}b_{11}+a_{01}b_{11} =$
   $a_{00}b_{01}+a_{01}b_{11}$

   $m_2+m_4 = (a_{10}+a_{11})b_{00}+a_{11}(b_{10}-b_{00}) = a_{10}b_{00}+a_{11}b_{00}+a_{11}b_{10}-a_{11}b_{00} =$

$a_{10}b_{00} + a_{11}b_{10}$

$m_1 + m_3 - m_2 + m_6 = (a_{00} + a_{11})(b_{00} + b_{11}) + a_{00}(b_{01} - b_{11}) - (a_{10} + a_{11})b_{00} + (a_{10} - a_{00})(b_{00} + b_{01}) =$
$a_{00}b_{00} + a_{11}b_{00} + a_{00}b_{11} + a_{11}b_{11} + a_{00}b_{01} - a_{00}b_{11} - a_{10}b_{00} - a_{11}b_{00} + a_{10}b_{00} - a_{00}b_{00} + a_{10}b_{01} - a_{00}b_{01}$
$= a_{10}b_{01} + a_{11}b_{11}$.

7. For the matrices given, Strassen's algorithm yields the following:

$$C = \left[\begin{array}{c|c} C_{00} & C_{01} \\ \hline C_{10} & C_{11} \end{array}\right] = \left[\begin{array}{c|c} A_{00} & A_{01} \\ \hline A_{10} & A_{11} \end{array}\right] \left[\begin{array}{c|c} B_{00} & B_{01} \\ \hline B_{10} & B_{11} \end{array}\right]$$

where

$$A_{00} = \begin{bmatrix} 1 & 0 \\ 4 & 1 \end{bmatrix}, \quad A_{01} = \begin{bmatrix} 2 & 1 \\ 1 & 0 \end{bmatrix}, \quad A_{10} = \begin{bmatrix} 0 & 1 \\ 5 & 0 \end{bmatrix}, \quad A_{11} = \begin{bmatrix} 3 & 0 \\ 2 & 1 \end{bmatrix},$$

$$B_{00} = \begin{bmatrix} 0 & 1 \\ 2 & 1 \end{bmatrix}, \quad B_{01} = \begin{bmatrix} 0 & 1 \\ 0 & 4 \end{bmatrix}, \quad B_{10} = \begin{bmatrix} 2 & 0 \\ 1 & 3 \end{bmatrix}, \quad B_{11} = \begin{bmatrix} 1 & 1 \\ 5 & 0 \end{bmatrix}.$$

Therefore,

$$\begin{aligned}
M_1 &= (A_{00} + A_{11})(B_{00} + B_{11}) = \begin{bmatrix} 4 & 0 \\ 6 & 2 \end{bmatrix} \begin{bmatrix} 1 & 2 \\ 7 & 1 \end{bmatrix} = \begin{bmatrix} 4 & 8 \\ 20 & 14 \end{bmatrix}, \\
M_2 &= (A_{10} + A_{11})B_{00} = \begin{bmatrix} 3 & 1 \\ 7 & 1 \end{bmatrix} \begin{bmatrix} 0 & 1 \\ 2 & 1 \end{bmatrix} = \begin{bmatrix} 2 & 4 \\ 2 & 8 \end{bmatrix}, \\
M_3 &= A_{00}(B_{01} - B_{11}) = \begin{bmatrix} 1 & 0 \\ 4 & 1 \end{bmatrix} \begin{bmatrix} -1 & 0 \\ -5 & 4 \end{bmatrix} = \begin{bmatrix} -1 & 0 \\ -9 & 4 \end{bmatrix}, \\
M_4 &= A_{11}(B_{10} - B_{00}) = \begin{bmatrix} 3 & 0 \\ 2 & 1 \end{bmatrix} \begin{bmatrix} 2 & -1 \\ -1 & 2 \end{bmatrix} = \begin{bmatrix} 6 & -3 \\ 3 & 0 \end{bmatrix}, \\
M_5 &= (A_{00} + A_{01})B_{11} = \begin{bmatrix} 3 & 1 \\ 5 & 1 \end{bmatrix} \begin{bmatrix} 1 & 1 \\ 5 & 0 \end{bmatrix} = \begin{bmatrix} 8 & 3 \\ 10 & 5 \end{bmatrix}, \\
M_6 &= (A_{10} - A_{00})(B_{00} + B_{01}) = \begin{bmatrix} -1 & 1 \\ 1 & -1 \end{bmatrix} \begin{bmatrix} 0 & 2 \\ 2 & 5 \end{bmatrix} = \begin{bmatrix} 2 & 3 \\ -2 & -3 \end{bmatrix}, \\
M_7 &= (A_{01} - A_{11})(B_{10} + B_{11}) = \begin{bmatrix} -1 & 1 \\ -1 & -1 \end{bmatrix} \begin{bmatrix} 3 & 1 \\ 6 & 3 \end{bmatrix} = \begin{bmatrix} 3 & 2 \\ -9 & -4 \end{bmatrix}.
\end{aligned}$$

Accordingly,

$$
\begin{aligned}
C_{00} &= M_1 + M_4 - M_5 + M_7 \\
&= \begin{bmatrix} 4 & 8 \\ 20 & 14 \end{bmatrix} + \begin{bmatrix} 6 & -3 \\ 3 & 0 \end{bmatrix} - \begin{bmatrix} 8 & 3 \\ 10 & 5 \end{bmatrix} + \begin{bmatrix} 3 & 2 \\ -9 & -4 \end{bmatrix} = \begin{bmatrix} 5 & 4 \\ 4 & 5 \end{bmatrix}, \\
C_{01} &= M_3 + M_5 \\
&= \begin{bmatrix} -1 & 0 \\ -9 & 4 \end{bmatrix} + \begin{bmatrix} 8 & 3 \\ 10 & 5 \end{bmatrix} = \begin{bmatrix} 7 & 3 \\ 1 & 9 \end{bmatrix}, \\
C_{10} &= M_2 + M_4 \\
&= \begin{bmatrix} 2 & 4 \\ 2 & 8 \end{bmatrix} + \begin{bmatrix} 6 & -3 \\ 3 & 0 \end{bmatrix} = \begin{bmatrix} 8 & 1 \\ 5 & 8 \end{bmatrix}, \\
C_{11} &= M_1 + M_3 - M_2 + M_6 \\
&= \begin{bmatrix} 4 & 8 \\ 20 & 14 \end{bmatrix} + \begin{bmatrix} -1 & 0 \\ -9 & 4 \end{bmatrix} - \begin{bmatrix} 2 & 4 \\ 2 & 8 \end{bmatrix} + \begin{bmatrix} 2 & 3 \\ -2 & -3 \end{bmatrix} = \begin{bmatrix} 3 & 7 \\ 7 & 7 \end{bmatrix}.
\end{aligned}
$$

That is,

$$
C = \begin{bmatrix} 5 & 4 & 7 & 3 \\ 4 & 5 & 1 & 9 \\ 8 & 1 & 3 & 7 \\ 5 & 8 & 7 & 7 \end{bmatrix}.
$$

8. For $n = 2^k$, the recurrence $A(n) = 7A(n/2) + 18(n/2)^2$ for $n > 1$, $A(1) = 0$, becomes

$$
A(2^k) = 7A(2^{k-1}) + \frac{9}{2}4^k \quad \text{for } k > 1, \quad A(1) = 0.
$$

Solving it by backward substitutions yields the following:

$$
\begin{aligned}
A(2^k) &= 7A(2^{k-1}) + \frac{9}{2}4^k \\
&= 7[7A(2^{k-2}) + \frac{9}{2}4^{k-1}] + \frac{9}{2}4^k = 7^2 A(2^{k-2}) + 7 \cdot \frac{9}{2}4^{k-1} + \frac{9}{2}4^k \\
&= 7^2[7A(2^{k-3}) + \frac{9}{2}4^{k-2}] + 7 \cdot \frac{9}{2}4^{k-1} + \frac{9}{2}4^k \\
&= 7^3 A(2^{k-3}) + 7^2 \cdot \frac{9}{2}4^{k-2} + 7 \cdot \frac{9}{2}4^{k-1} + \frac{9}{2}4^k \\
&= \ldots \\
&= 7^k A(2^{k-k}) + \frac{9}{2}\sum_{i=0}^{k-1} 7^i 4^{k-i} = 7^k \cdot 0 + \frac{9}{2}4^k \sum_{i=0}^{k-1} \left(\frac{7}{4}\right)^i \\
&= \frac{9}{2}4^k \frac{(7/4)^k - 1}{(7/4) - 1} = 6(7^k - 4^k).
\end{aligned}
$$

Returning back to the variable $n = 2^k$, we obtain

$$A(n) = 6(7^{\log_2 n} - 4^{\log_2 n}) = 6(n^{\log_2 7} - n^2).$$

(Note that the number of additions in Strassen's algorithm has the same order of growth as the number of multiplications: $\Theta(n^s)$ where $s = n^{\log_2 7} \approx n^{2.807}$.)

9. The recurrence for the number of multiplications in Pan's algorithm is

$$M(n) = 143640M(n/70) \quad \text{for } n > 1, \qquad M(1) = 1.$$

Solving it for $n = 70^k$ or applying the Master Theorem yields $M(n) \in \Theta(n^p)$ where

$$p = \log_{70} 143640 = \frac{\ln 143640}{\ln 70} \approx 2.795.$$

This number is slightly smaller than the exponent of Strassen's algorithm

$$s = \log_2 7 = \frac{\ln 7}{\ln 2} \approx 2.807.$$

10. n/a

Exercises 5.5

1. a. For the one-dimensional version of the closest-pair problem, i.e., for the problem of finding two closest numbers among a given set of n real numbers, design an algorithm that is directly based on the divide-and-conquer technique and determine its efficiency class.

   b. Is it a good algorithm for this problem?

2. a. Prove that the divide-and-conquer algorithm for the closest-pair problem examines, for every point p in the vertical strip (see Figures 5.7a and 5.7b), no more than seven other points that can be closer to p than d_{min}, the minimum distance between two points encountered by the algorithm up to that point.

3. Consider the version of the divide-and-conquer two-dimensional closest-pair algorithm in which, instead of presorting input set P, we simply sort each of the two sets P_l and P_r in nondecreasing order of their y coordinates on each recursive call. Assuming that sorting is done by mergesort, set up a recurrence relation for the running time in the worst case and solve it for $n = 2^k$.

4. Implement the divide-and-conquer closest-pair algorithm, outlined in this section, in the language of your choice.

5. Find on the Web a visualization of an algorithm for the closest-pair problem. What algorithm does this visualization represent?

6. The ***Voronoi polygon*** for a point p of a set S of points in the plane is defined to be the perimeter of the set of all points in the plane closer to p than to any other point in S. The union of all the Voronoi polygons of the points in S is called the ***Voronoi diagram*** of S.

   a. What is the Voronoi diagram for a set of three points?

   b. Find a visualization of an algorithm for generating the Voronoi diagram on the Web and study a few examples of such diagrams. Based on your observations, can you tell how the solution to the previous question is generalized to the general case?

7. Explain how one can find point $p_{\max}$ in the quickhull algorithm analytically.

8. What is the best-case efficiency of quickhull?

9. Give a specific example of inputs that make quickhull run in quadratic time.

10. Implement quickhull in the language of your choice.

11. *Creating decagons* There are 1000 points in the plane, no three of them on the same line. Devise an algorithm to construct 100 decagons with their vertices at these points. The decagons need not be convex, but each of them has to be simple, i.e., its boundary should not cross itself and no two decagons may have a common point.

12. *Shortest path around* There is a fenced area in the two-dimensional Euclidean plane in the shape of a convex polygon with vertices at points $p_1(x_1, y_1)$, $p_2(x_2, y_2), ..., p_n(x_n, y_n)$ (not necessarily in this order). There are two more points, $a(x_a, y_a)$ and $b(x_b, y_b)$ such that $x_a < \min\{x_1, x_2, ..., x_n\}$ and $x_b > \max\{x_1, x_2, ..., x_n\}$. Design a reasonably efficient algorithm for computing the length of the shortest path between a and b. [ORo98]

Hints to Exercises 5.5

1. a. How many points need to be considered in the combining-solutions stage of the algorithm?

   b. Design a simpler algorithm in the same efficiency class.

2. Divide the rectangle in Figure 5.7b into eight congruent rectangles and show that each of these rectangles can contain no more than one point of interest.

3. Recall (see Section 5.1) that the number of comparisons made by mergesort in the worst case is $C_{worst}(n) = n \log_2 n - n + 1$ (for $n = 2^k$). You may use just the highest-order term of this formula in the recurrence you need to set up.

4. n/a

5. n/a

6. The answer to part (a) comes directly from a textbook on plane geometry.

7. Use the formula relating the value of a determinant with the area of a triangle.

8. It must be in $\Omega(n)$, of course. (Why?)

9. Design a sequence of n points for which the algorithm decreases the problem's size just by 1 on each of its recursive calls.

10. n/a

11. Apply an idea used in this section to construct a decagon with its vertices at ten given points.

12. The path cannot cross inside the fenced area, but it can go along the fence.

Solutions to Exercises 5.5

1. a. Assuming that the points are sorted in increasing order, we can find the closest pair (or, for simplicity, just the distance between two closest points) by comparing three distances: the distance between the two closest points in the first half of the sorted list, the distance between the two closest points in its second half, and the distance between the rightmost point in the first half and the leftmost point in the second half. Therefore, after sorting the numbers of a given array $P[0..n-1]$ in increasing order, we can call $\mathit{ClosestNumbers}(P[0..n-1])$, where

   Algorithm $\mathit{ClosestNumbers}(P[l..r])$
   //A divide-and-conquer alg. for the one-dimensional closest-pair problem
   //Input: A subarray $P[l..r]$ $(l \le r)$ of a given array $P[0..n-1]$
   // of real numbers sorted in nondecreasing order
   //Output: The distance between the closest pair of numbers
   if $r = l$ **return** ∞
   else if $r - l = 1$ **return** $P[r] - P[l]$
   else return $\mathit{min}\{\mathit{ClosestNumbers}(P[l..\lfloor(l+r)/2\rfloor]),$
   $\mathit{ClosestNumbers}(P[(\lfloor(l+r)/2\rfloor + 1..r]),$
   $P[\lfloor(l+r)/2\rfloor + 1] - P[\lfloor(l+r)/2\rfloor]\}$

   For $n = 2^k$, the recurrence for the running time $T(n)$ of this algorithm is

   $$T(n) = 2T(n/2) + c.$$

   Its solution, according to the Master Theorem, is in $\Theta(n^{\log_2 2}) = \Theta(n)$. If sorting of the input's numbers is done with a $\Theta(n \log n)$ algorithm such as mergesort, the overall running time will be in $\Theta(n \log n) + \Theta(n) = \Theta(n \log n)$.

   b. A simpler algorithm can sort the numbers given (e.g., by mergesort) and then compare the distances between the adjacent elements in the sorted list. The resulting algorithm has the same $\Theta(n \log n)$ efficiency but it is arguably simpler than the divide-and-conquer algorithms above.

   Note: In fact, any algorithm that solves this problem must be in $\Omega(n \log n)$ (see Problem 11 in Exercises 11.1).

2.

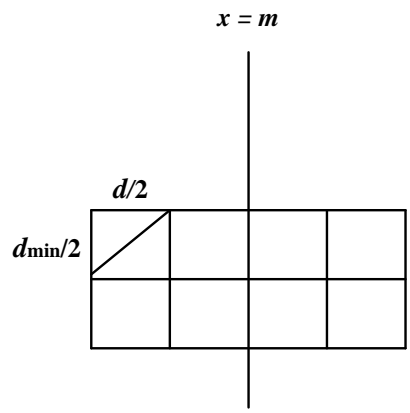

Since both sides of each of the eight rectangles is no larger than $d/2$, the distance between any two of its points cannot exceed the length of its diagonal, which is equal to $\sqrt{(d/2)^2 + (d/2)^2} < d$. Hence each rectangle cannot contain two or more points with a distance greater than or equal

to d, and therefore all of them cannot contian more than eight such points.

3. $T(n) = 2T(n/2) + 2\frac{n}{2}\log_2\frac{n}{2}$ for $n > 2$ (and $n = 2^k$), $T(2) = 1$.

   Thus, $T(2^k) = 2T(2^{k-1}) + 2^k(k-1)$. Solving it by backward substitutions yields the following:

$$
\begin{aligned}
& T(2^k) = 2T(2^{k-1}) + 2^k(k-1) \\
= \;& 2[2T(2^{k-2}) + 2^{k-1}(k-2)] + 2^k(k-1) = 2^2T(2^{k-2}) + 2^k(k-2) + 2^k(k-1) \\
= \;& 2^2[2T(2^{k-3}) + 2^{k-2}(k\text{-}3)] + 2^k(k\text{-}2) + 2^k(k\text{-}1) = 2^3T(2^{k-3}) + 2^k(k\text{-}3) + 2^k(k\text{-}2) + 2^k(k\text{-}1) \\
& \ldots \\
= \;& 2^iT(2^{k-i}) + 2^k(k-i) + 2^k(k-i+1) + \cdots + 2^k(k-1) \\
& \ldots \\
= \;& 2^{k-1}T(2^1) + 2^k + 2^k2 + \cdots + 2^k(k-1) \\
= \;& 2^{k-1} + 2^k(1 + 2 + \cdots + (k-1)) = 2^{k-1} + 2^k\frac{(k-1)k}{2} \\
= \;& 2^{k-1}(1 + (k-1)k) = \frac{n}{2}(1 + (\log_2 n - 1)\log_2 n) \in \Theta(n\log^2 n).
\end{aligned}
$$

4. n/a

5. n/a

6. a.

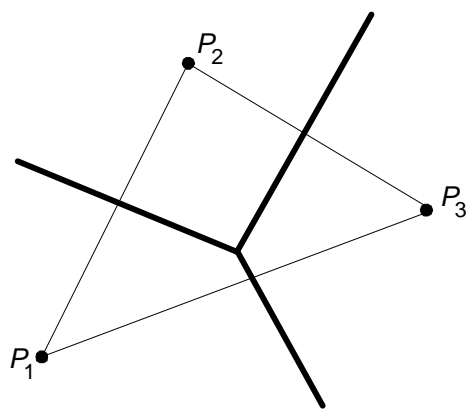

The Voronoi diagram of three points not on the same line is formed by the perpendicular bisectors of the sides of the triangle with vertices at p_1, p_2, and p_3:

(If p_1, p_2, and p_3 lie on the same line, with p_2 between p_1 and p_3, the Voronoi diagram is formed by the perpendicular bisectors of the segments with the endpoints at p_1 and p_2 and at p_2 and p_3.)

b. The Voronoi polygon of a set of points is made up of perpendicular bisectors; a point of their intersection has at least three of the set's points nearest to it.

7. Since all the points in question serve as the third vertex for triangles with the same base P_1P_n, the farthest point is the one that maximizes the area of such a triangle. The area of a triangle, in turn, can be computed as one half of the magnitude of the determinant

$$\begin{vmatrix} x_1 & y_1 & 1 \\ x_2 & y_2 & 1 \\ x_3 & y_3 & 1 \end{vmatrix} = x_1y_2 + x_3y_1 + x_2y_3 - x_3y_2 - x_2y_1 - x_1y_3.$$

In other words, $P_{\max}$ is a point whose coordinates (x_3, y_3) maximize the absolute value of the above expression in which (x_1, y_1) and (x_2, y_2) are the coordinates of P_1 and P_n, respectively.

8. If all n points lie on the same line, both S_1 and S_2 will be empty and the convex hull (a line segment) will be found in linear time, assuming that the input points have been already sorted before the algorithm begins. Note: Any algorithm that finds the convex hull for a set of n points must be in $\Omega(n)$ because all n points must be processed before the convex hull is found.

9. Among many possible answers, one can take two endpoints of the horizontal diameter of some circumference as points p_1 and p_n and obtain the other points p_i, $i = 2, ..., n-1$, of the set in question by placing them successively in the middle of the circumference's upper arc between p_{i-1} and p_n.

10. n/a

11.

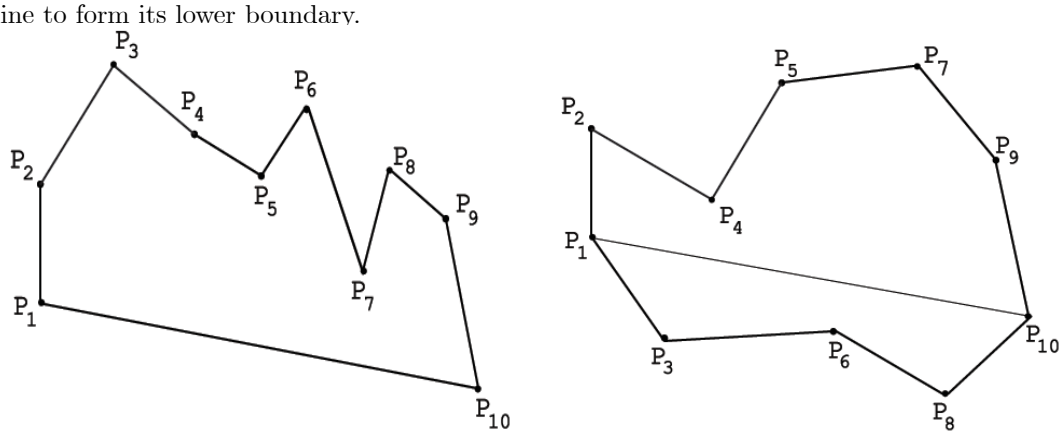

We assume without loss of generality that the points are numbered left to right from 1 to 1000, with ties, if any, resolved by numbering a lower of the two points first. Consider the first ten points $p_1, ..., p_{10}$ and draw the straight line connecting p_1 and p_{10} There are two cases: either all the other eight points $p_2, ..., p_9$ lie on the same side of this line (see the left figure below) or they lie on both sides of the line (see the right figure below). In the former case, a decagon can be obtained by connecting the points $p_1, ..., p_{10}$ in this order, with the line connecting p_1 and p_{10} also serving as one of the decagon's sides. If the points $p_2, ..., p_9$ lie on both sides of the line connecting p_1 and p_{10}, a decagon is obtained by connecting consecutive pairs of the points on or above this line to form its upper boundary and connecting consecutive pairs of the points on or below this line to form its lower boundary.

All the 1990 remaining points would be to the right of the constructed decagon except, possibly, for the leftmost point p_{11} that can be on the same vertical line as p_{10}, the rightmost point of the constructed decagon. Hence, using the same method, we can construct a decagon with its vertices at the next ten points $p_{11}, ..., p_{20}$, and it will not intersect with the first decagon. Repeating this step for every consecutive ten points on the list solves the problem.

12. Find the upper and lower hulls of the set $\{a, b, p_1, ..., p_n\}$ (e.g., by quickhull), compute their lengths (by summing up the lengths of the line segments making up the polygonal chains), and return the smaller of the two.

This file contains the exercises, hints, and solutions for Chapter 6 of the book "Introduction to the Design and Analysis of Algorithms," 3rd edition, by A. Levitin. The problems that might be challenging for at least some students are marked by $\triangleright$; those that might be difficult for a majority of students are marked by $\blacktriangleright$.

Exercises 6.1

1. Consider the problem of finding the distance between the two closest numbers in an array of n numbers. (The distance between two numbers x and y is computed as $|x - y|$.)

   a. Design a presorting-based algorithm for solving this problem and determine its efficiency class.

   b. Compare the efficiency of this algorithm with that of the brute-force algorithm (see Problem 9 in Exercises 1.2).

2. Let $A = \{a_1,..., a_n\}$ and $B = \{b_1, ..., b_m\}$ be two sets of numbers. Consider the problem of finding their intersection, i.e., the set C of all the numbers that are in both A and B.

   a. Design a brute-force algorithm for solving this problem and determine its efficiency class.

   b. Design a presorting-based algorithm for solving this problem and determine its efficiency class.

3. Consider the problem of finding the smallest and largest elements in an array of n numbers.

   a. Design a presorting-based algorithm for solving this problem and determine its efficiency class.

   b. Compare the efficiency of the three algorithms: (i) the brute-force algorithm, (ii) this presorting-based algorithm, and (iii) the divide-and-conquer algorithm (see Problem 2 in Exercises 5.1).

4. Estimate how many searches will be needed to justify time spent on presorting an array of 10^3 elements if sorting is done by mergesort and searching is done by binary search. (You may assume that all searches are for elements known to be in the array.) What about an array of 10^6 elements?

5. To sort or not to sort? Design a reasonably efficient algorithm for solving each of the following problems and determine its efficiency class.

   a. You are given n telephone bills and m checks sent to pay the bills

($n \geq m$). Assuming that telephone numbers are written on the checks, find out who failed to pay. (For simplicity, you may also assume that only one check is written for a particular bill and that it covers the bill in full.)

b. You have a file of n student records indicating each student's number, name, home address, and date of birth. Find out the number of students from each of the 50 U.S. states.

6.

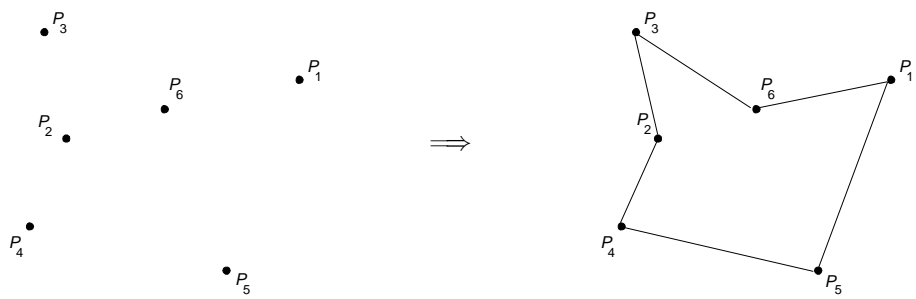

$\triangleright$ Given a set of $n \geq 3$ points in the Cartesian plane, connect them in a simple polygon, i.e., a closed path through all the points so that its line segments (the polygon's edges) do not intersect (except for neighboring edges at their common vertex). For example,

a. Does the problem always have a solution? Does it always have a unique solution?

b. Design a reasonably efficient algorithm for solving this problem and indicate its efficiency class.

7. $\triangleright$ You have an array of n numbers and a number s. Find out whether the array contains two elements whose sum is s. (For example, for the array 5, 9, 1, 3 and $s = 6$, the answer is yes, but for the same array and $s = 7$, the answer is no.) Design an algorithm for this problem with a better than quadratic time efficiency.

8. $\triangleright$ You have a list of n open intervals (a_1, b_1), (a_2, b_2),..., (a_n, b_n) on the real line. (An open interval (a, b) comprises all the points strictly between its endpoints a and b, i.e., $(a, b) = \{x|\ a < x < b\}$.) Find the maximum number of these intervals that have a common point. For example, for the intervals (1, 4), (0, 3), (-1.5, 2), (3.6, 5), this maximum number is 3. Design an algorithm for this problem with a better than quadratic time efficiency.

9. *Number placement* Given a list of n distinct integers and a sequence of n boxes with pre-set inequality signs inserted between them, design an algorithm that places the numbers into the boxes to satisfy those inequalities.

For example, the numbers 4, 6, 3, 1, 8 can be placed in the five boxes as shown below:

$$\boxed{1} < \boxed{8} > \boxed{3} < \boxed{4} < \boxed{6}$$

10. ▷ *Maxima searching*
a.

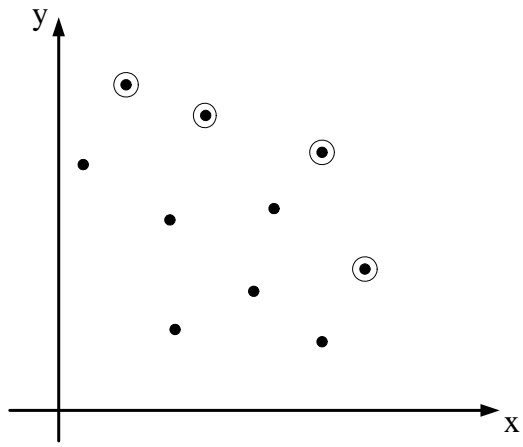

A point (x_i, y_i) in the Cartesian plane is said to be dominated by point (x_j, y_j) if $x_i \leq x_j$ and $y_i \leq y_j$ with at least one of the two inequalities being strict. Given a set of n points, one of them is said to be a **maximum** of the set if it is not dominated by any other point in the set. For example, in the figure below, all the maximum points of the set of ten points are circled.

Design an efficient algorithm for finding all the maximum points of a given set of n points in the Cartesian plane. What is the time efficiency class of your algorithm?

b. Give a few real-world applications of this algorithm.

11. ▷ *Anagram detection*
a. Design an efficient algorithm for finding all sets of anagrams in a large file such as a dictionary of English words [Ben00]. For example, *eat, ate,* and *tea* belong to one such a set.

b. Write a program implementing the algorithm.

Hints to Exercises 6.1

1. This problem is similar to one of the examples in this section.

2. a. Compare every element in one set with all the elements in the other.

   b. In fact, you can use presorting in three different ways: sort elements of just one of the sets, sort elements of each of the sets separately, and sort elements of the two sets together.

3. a. How do we find the smallest and largest elements in a sorted list?

   b. The brute-force algorithm and the divide-and-conquer algorithm are both linear.

4. Use the known results about the average-case comparison numbers of the algorithms in this question.

5. a. The problem is similar to one of the preceding problems in these exercises.

   b. How would you solve this problem if the student information were written on index cards? Better yet, think how somebody else, who has never taken a course on algorithms but possesses a good dose of common sense, would solve this problem.

6. a. Many problems of this kind have exceptions for one particular configuration of points. As to the question about a solution's uniqueness, you can get the answer by considering a few small "random" instances of the problem.

   b. Construct a polygon for a few small "random" instances of the problem. Try to construct polygons in some systematic fashion.

7. It helps to think about real numbers as ordered points on the real line. Considering the special case of $s = 0$, with a given array containing both negative and positive numbers, might be helpful, too.

8. After sorting the a_i's and b_i's, the problem can be solved in linear time.

9. Start by sorting the number list given.

10. a. Sort the points in nondecreasing order of their x coordinates and then scan them right to left.

    b. Think of choice problems with two desirable characteristics to take into account.

11. Use the presorting idea twice.

Solutions to Exercises 6.1

1. a. Sort the array first and then scan it to find the smallest difference between two successive elements $A[i]$ and $A[i+1]$ $(0 \le i \le n-2)$.

   b. The time efficiency of the brute-force algorithm is in $\Theta(n^2)$ because the algorithm considers $n(n-1)/2$ pairs of the array's elements. (In the crude version given in Problem 9 of Exercises 1.2, the same pair is considered twice but this doesn't change the efficiency's order, of course.) If the presorting is done with a $O(n \log n)$ algorithm, the running time of the entire algorithm will be in

$$O(n \log n) + \Theta(n) = O(n \log n).$$

2. a. Initialize a list to contain elements of $C = A \cap B$ to empty. Compare every element a_i in A with successive elements of B: if $a_i = b_j$, add this value to the list C and proceed to the next element in A. (In fact, if $a_i = b_j$, b_j need not be compared with the remaining elements in A and may be deleted from B.) In the worst case of input sets with no common elements, the total number of element comparisons will be equal to nm, putting the algorithm's efficiency in $O(nm)$.

   b. First solution: Sort elements of one of the sets, say, A, stored in an array. Then use binary search to search for each element of B in the sorted array A: if a match is found, add this value to the list C. If sorting is done with a $O(n \log n)$ algorithm, the total running time will be in

$$O(n \log n) + mO(\log n) = O((m+n) \log n).$$

   Note that the efficiency formula implies that it is more efficient to sort the smaller one of the two input sets.

   Second solution: Sort the lists representing sets A and B, respectively. Scan the lists in the mergesort-like manner but output only the values common to the two lists. If sorting is done with a $O(n \log n)$ algorithm, the total running time will be in

$$O(n \log n) + O(m \log m) + O(n+m) = O(s \log s) \quad \text{where } s = \max\{n, m\}.$$

   Third solution: Combine the elements of both A and B in a single list and sort it. Then scan this sorted list by comparing pairs of its consecutive elements: if $L_i = L_{i+1}$, add this common value to the list C and

increment i by two. If sorting is done with an $n \log n$ algorithm, the total running time will be in

$$O((n+m)\log(n+m)) + \Theta(n+m) = O(s \log s) \quad \text{where } s = \max\{n, m\}.$$

3. a. Sort the list and return its first and last elements as the values of the smallest and largest elements, respectively. Assuming the efficiency of the sorting algorithm used is in $O(n \log n)$, the time efficiency of the entire algorithm will be in

$$O(n \log n) + \Theta(1) + \Theta(1) = O(n \log n).$$

b. The brute-force algorithm and the divide-and-conquer algorithm are both linear, and, hence, superior to the presorting-based algorithm.

4. Let k be the smallest number of searches needed for the sort–binary search algorithm to make fewer comparisons than k searches by sequential search (for average successful searches). Assuming that a sorting algorithm makes about $n \log n$ comparisons on the average and using the formulas for the average number of key comparisons for binary search (about $\log_2 n$) and sequential search (about $n/2$), we get the following inequality

$$n \log_2 n + k \log_2 n \leq kn/2.$$

Thus, we need to find the smallest value of k so that

$$k \geq \frac{n \log_2 n}{n/2 - \log_2 n}.$$

Substituting $n = 10^3$ into the right-hand side yields $k_{\min} = 21$; substituting $n = 10^6$ yields $k_{\min} = 40$.

Note: For large values of n, we can simplify the last inequality by eliminating the relatively insignificant term $\log_2 n$ from the denominator of the right-hand side to obtain

$$k \geq \frac{n \log_2 n}{n/2} \quad \text{or} \quad k \geq 2 \log_2 n.$$

This inequality would yield the answers of 20 and 40 for $n = 10^3$ and $n = 10^6$, respectively.

5. a. The following algorithm will beat the brute-force comparisons of the telephone numbers on the bills and the checks: Using an efficient sorting algorithm, sort the bills and sort the checks. (In both cases, sorting has

to be done with respect to their telephone numbers, say, in increasing order.) Then do a merging-like scan of the two sorted lists by comparing the telephone numbers b_i and c_j on the current bill and check, respectively: if $b_i < c_j$, add b_i to the list of unpaid telephone numbers and increment i; if $b_i > c_j$, increment j; if $b_i = c_j$, increment both i and j. Stop as soon as one of the two lists becomes empty and append all the remaining telephone numbers on the bill list, if any, to the list of the unpaid ones.

The time efficiency of this algorithm will be in

$$O(n \log n) + O(m \log m) + O(n + m) \underset{n \geq m}{=} O(n \log n).$$

This is superior to the $O(nm)$ efficiency of the brute-force algorithm (but inferior, for the average case, to solving this problem with hashing discussed in Section 7.3).

b. Initialize 50 state counters to zero. Scan the list of student records and, for a current student record, increment the corresponding state counter. The algorithm's time efficiency will be in $\Theta(n)$, which is superior to any algorithm that uses presorting of student records by a comparison-based algorithm.

6. a. The problem has a solution if and only if all the points don't lie on the same line. And, if a solution exists, it may not be unique.

b.

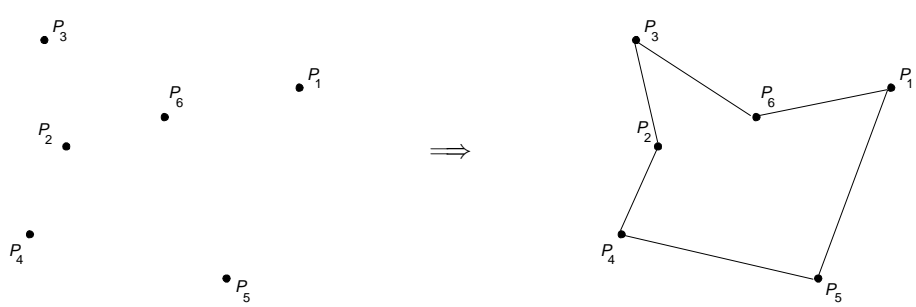

Find the lowest point P^*, i.e., the one with the smallest y coordinate. in the set. (If there is a tie, take, say, the leftmost among them, i.e., the one with the smallest x coordinate.) For each of the other $n-1$ points, compute its angle in the polar coordinate system with the origin at P^* and sort the points in increasing order of these angles, breaking ties in favor of a point closer to P^*. (Instead of the angles, you can use the line slopes with respect to the horizontal line through P^*.) Connect the points in the order generated, adding the last segment to return to P^*.

Finding the lowest point P^* is in $\Theta(n)$, computing the angles (slopes) is in $\Theta(n)$, sorting the points according to their angles can be done with a $O(n \log n)$ algorithm. The efficiency of the entire algorithm is in $O(n \log n)$.

7. Assume first that $s = 0$. Then $A[i] + A[j] = 0$ if and only if $A[i] = -A[j]$, i.e., these two elements have the same absolute value but opposite signs. We can check for presence of such elements in a given array in several different ways. If all the elements are known to be distinct, we can simply replace each element $A[i]$ by its absolute value $|A[i]|$ and solve the element uniqueness problem for the array of the absolute values in $O(n \log n)$ time with the presorting based algorithm. If a given array can have equal elements, we can modify our approach as follows: We can sort the array in nondecreasing order of their absolute values (e.g., -6, 3, -3, 1, 3 becomes 1, 3, -3, 3, -6), and then scan the array sorted in this fashion to check whether it contains a consecutive pair of elements with the same absolute value and opposite signs (e.g., 1, 3, -3, 3, -6 does). If such a pair of elements exists, the algorithm returns yes, otherwise, it returns no.

   The case of an arbitrary value of s is reduced to the case of $s = 0$ by the following substitution: $A[i]+A[j] = s$ if and only if $(A[i]-s/2)+(A[j]-s/2) = 0$. In other words, we can start the algorithm by subtracting $s/2$ from each element and then proceed as described above.

   (Note that we took advantage of the instance simplification idea twice: by reducing the problem's instance to one with $s = 0$ and by presorting the array.)

8. Sort all the a_i's and b_j's by a $O(n \log n)$ algorithm in a single nondecreasing list, treating b_j as if it were smaller than a_i in case of the tie $a_i = b_j$. Scan the list left to right computing the running difference D between the number of a_i's and b_j's seen so far. In other words, initialize D to 0 and then increment or decrement it by 1 depending on whether the next element on the list is a left endpoint a_i or a right endpoint b_j, respectively. The maximum value of D is the number in question.

   Note 1: One can also implement this algorithm by sorting a_i's and b_j's separately and then computing the running difference D by merging-like processing of the two sorted lists.

   Note 2: This solution is suggested by D. Ginat in his paper "Algorithmic Pattern and the Case of the Sliding Delta," *SIGCSE Bulletin*, vol. 36, no. 2 (June 2004), pp. 29-33.

9. Start by sorting the list in increasing order. Then repeat the following $n-1$ times: If the first inequality sign is "<", place the first (smallest) number in the first box; otherwise, place there the last (largest) number. After that, delete the number from the list and the box it was put in. Finally, when just a single number remains, place it in the remaining box.

   Note: The problem was posted on a Web page of *The Math Circle* at www.themathcircle.org/researchproblems.php (accessed Oct. 4, 2010).

10. a.

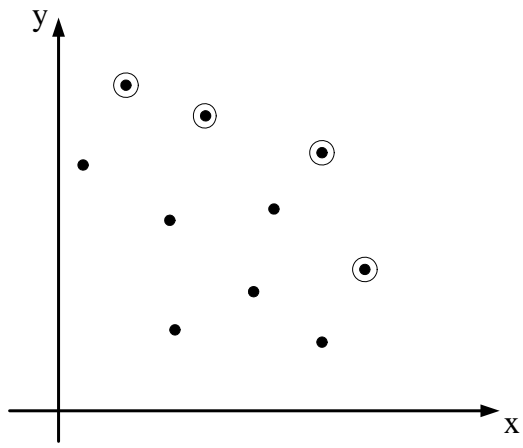

Sort the points in nondecreasing order of their x-coordinates resolving ties by listing first a point with a smaller y-coordinate. Then scan the sorted list right to left outputting the points with the strictly largest y-coordinate seen so far during this scan. All the outputted points and only them are the maximum points of the set.

   Let $(\bar{x}, \bar{y})$ be a point outputted by the algorithm. This means that it has a larger y-coordinate than any point previously encountered by the right-to-left scan, i.e., any point with a larger x coordinate. Hence, none of those points can dominate $(\bar{x}, \bar{y})$. No any point to be encountered later in the scan can dominate this point either: all of them have either a smaller x coordinate or the same x-coordinate but a smaller y-coordinate. Conversely, if a point is not outputted by the algorithm, it is dominated by another point in the set and hence is not a maximum point.

   Note: The algorithm is mentioned by Jon Bentley in his paper "Multidimensional divide-and-conquer," *Communications of the ACM*, vol. 23, no. 4 (April 1980), 214–229.

11. First, attach to every word in the file—as another field of the word's record, for example—its signature defined as the string of the word's letters in alphabetical order. Obviously, words belong to the same anagram set if and

only if they have the same signature. Sort the records in alphabetical order of their signatures. Scan the list to identify contiguous subsequences, of length greater than one, of records with the same signature.

Note: Jon Bentley describes a real-life application where a similar problem occurred in [Ben00], p.17, Problem 6.

Exercises 6.2

1. Solve the following system by Gaussian elimination.

$$\begin{aligned} x_1 + x_2 + x_3 &= 2 \\ 2x_1 + x_2 + x_3 &= 3 \\ x_1 - x_2 + 3x_3 &= 8. \end{aligned}$$

2. a. Solve the system of the previous question by the LU decomposition method.

   b. From the standpoint of general algorithm design techniques, how would you classify the LU-decomposition method?

3. Solve the system of Problem 1 by computing the inverse of its coefficient matrix and then multiplying it by the vector on the right-hand side.

4. Would it be correct to get the efficiency class of the elimination stage of Gaussian elimination as follows?

$$\begin{aligned} C(n) &= \sum_{i=1}^{n-1} \sum_{j=i+1}^{n} \sum_{k=i}^{n+1} 1 = \sum_{i=1}^{n-1} (n+2-i)(n-i) \\ &= \sum_{i=1}^{n-1} [(n+2)n - i(2n+2) + i^2] \\ &= \sum_{i=1}^{n-1} (n+2)n - \sum_{i=1}^{n-1} (2n+2)i + \sum_{i=1}^{n-1} i^2. \end{aligned}$$

   Since $s_1(n) = \sum_{i=1}^{n-1} (n+2)n \in \Theta(n^3)$, $s_2(n) = \sum_{i=1}^{n-1} (2n+2)i \in \Theta(n^3)$, and $s_3(n) = \sum_{i=1}^{n-1} i^2 \in \Theta(n^3)$, $s_1(n) - s_2(n) + s_3(n) \in \Theta(n^3)$.

5. Write pseudocode for the back-substitution stage of Gaussian elimination and show that its running time is in $\Theta(n^2)$.

6. Assuming that division of two real numbers takes three times longer than their multiplication, estimate how much faster *BetterForwardElimination* is than *ForwardElimination*. (Of course, you should also assume that a compiler is not going to eliminate the inefficiency in *ForwardElimination*.)

7. a. Give an example of a system of two linear equations in two unknowns that has a unique solution and solve it by Gaussian elimination.

   b. Give an example of a system of two linear equations in two unknowns that has no solution and apply Gaussian elimination to it.

   c. Give an example of a system of two linear equations in two unknowns that has infinitely many solutions and apply Gaussian elimination to it.

8. The ***Gauss-Jordan elimination*** method differs from Gaussian elimination in that the elements above the main diagonal of the coefficient matrix are made zero at the same time and by the same use of a pivot row as the elements below the main diagonal.

   a. Apply the Gauss-Jordan method to the system of Problem 1 of these exercises.

   b. What general design technique is this algorithm based on?

   c.▷ In general, how many multiplications are made by this method while solving a system of n equations in n unknowns? How does this compare with the number of multiplications made by the Gaussian elimination method in both its elimination and its back-substitution stages?

9. A system $Ax = b$ of n linear equations in n unknowns has a unique solution if and only if $\det A \neq 0$. Is it a good idea to check this condition before applying Gaussian elimination to the system?

10. a. Apply Cramer's rule to solve the system of Problem 1 of these exercises.

    b. Estimate how many times longer it will take to solve a system of n linear equations in n unknowns by Cramer's rule than by Gaussian elimination. Assume that all the determinants in Cramer's rule formulas are computed independently by Gaussian elimination.

11. ▶ *Lights out* This one-person game is played on an $n \times n$ board composed of 1×1 light panels. Each panel has a switch that can be turned on and off, thereby toggling the on/off state of this and four vertically and horizontally adjacent panels. (Of course, toggling a corner square affects the total of three panels, and toggling a noncorner panel on the board's border affects the total of four squares.) Given an initial subset of lighted squares, the goal is to turn all the lights off.

    (a) Show that an answer can be found by solving a system of linear equations with 0/1 coefficients and right-hand sides using modulo 2 arithmetic.

    (b) Use Gaussian elimination to solve the 2×2 "all-ones" instance of this problem, where all the panels of the 2×2 board are initially lit.

    (c) Use Gaussian elimination to solve the 3×3 "all-ones" instance of this problem, where all the panels of the 3×3 board are initially lit.

Hints to Exercises 6.2

1. Trace the algorithm as we did in solving another system in the section.

2. a. Use the Gaussian elimination results as explained in the text.

   b. It is one of the varieties of the transform-and-conquer technique. Which one?

3. To find the inverse, you can either solve the system with three simultaneous right-hand side vectors representing the columns of the 3-by-3 identity matrix or use the LU decomposition of the system's coefficient matrix found in Problem 2.

4. Though the final answer is correct, its derivation contains an error you have to find.

5. Pseudocode of this algorithm is quite straightforward. If you are in doubt, see the section's example tracing the algorithm. The order of growth of the algorithm's running time can be estimated by following the standard plan for the analysis of nonrecursive algorithms.

6. Estimate the ratio of the algorithm running times by using the approximate formulas for the number of divisions and the number of multiplications in both algorithms.

7. a. This is a "normal" case: one of the two equations should not be proportional to the other.

   b. The coefficients of one equation should be the same or proportional to the corresponding coefficients of the other equation, whereas the right-hand sides should not.

   c. The two equations should be either the same or proportional to each other (including the right-hand sides).

8. a. Manipulate the matrix rows above a pivot row the same way the rows below the pivot row are changed.

   b. Are the Gauss-Jordan method and Gaussian elimination based on the same algorithm design technique or on different ones?

   c. Derive the formula for the number of multiplications in the Gauss-Jordan method the same way it was done for Gaussian elimination in the section.

9. How long will it take to compute the determinant compared to the time needed to apply Gaussian elimination to the system?

10. a. Apply Cramer's rule to the system given.

    b. How many distinct determinants are there in the Cramer's rule formulas?

11. a. If x_{ij} is the number of times the panel in the ith row and jth column needs to be toggled in a solution, what can be said about x_{ij}? After you answer this question, show that the binary matrix representing an initial state of the board can be represented as a linear combination (in modulo 2 arithmetic) of n^2 binary matrices each representing the affect of toggling an individual panel.

    b. Set up a system of four equations in four unknowns (see part a) and solve it by Gaussian elimination performing all operations in modulo-2 arithmetic.

    c. If you believe that a system of nine equations in nine unknowns is too large to solve by hand, write a program to solve the problem.

Solutions to Exercises 6.2

1. a. Solve the following system by Gaussian elimination

$$\begin{aligned} x_1 + x_2 + x_3 &= 2 \\ 2x_1 + x_2 + x_3 &= 3 \\ x_1 - x_2 + 3x_3 &= 8 \end{aligned}$$

$$\begin{bmatrix} 1 & 1 & 1 & 2 \\ 2 & 1 & 1 & 3 \\ 1 & -1 & 3 & 8 \end{bmatrix} \quad \begin{array}{l} \text{row 2 - } \frac{2}{1}\text{row 1} \\ \text{row 3 - } \frac{1}{1}\text{row 1} \end{array}$$

$$\begin{bmatrix} 1 & 1 & 1 & 2 \\ 0 & -1 & -1 & -1 \\ 0 & -2 & 2 & 6 \end{bmatrix} \quad \text{row 3 - } \frac{-2}{-1}\text{row 2}$$

$$\begin{bmatrix} 1 & 1 & 1 & 2 \\ 0 & -1 & -1 & -1 \\ 0 & 0 & 4 & 8 \end{bmatrix}$$

Then, by backward substitutions, we obtain the solution as follows:

$x_3 = 8/4 = 2,\ x_2 = (-1 + x_3)/(-1) = -1,$ and $x_1 = (2 - x_3 - x_2)/1 = 1.$

2. a. Repeating the elimination stage (or using its results obtained in Problem 1), we get the following matrices L and U:

$$L = \begin{bmatrix} 1 & 0 & 0 \\ 2 & 1 & 0 \\ 1 & 2 & 1 \end{bmatrix}, \quad U = \begin{bmatrix} 1 & 1 & 1 \\ 0 & -1 & -1 \\ 0 & 0 & 4 \end{bmatrix}.$$

On substituting $y = Ux$ into $LUx = b$, the system $Ly = b$ needs to be solved first. Here, the augmented coefficient matrix is:

$$\begin{bmatrix} 1 & 0 & 0 & 2 \\ 2 & 1 & 0 & 3 \\ 1 & 2 & 1 & 8 \end{bmatrix}$$

Its solution is

$$y_1 = 2, \quad y_2 = 3 - 2y_1 = -1, \ y_3 = 8 - y_1 - 2y_2 = 8.$$

Solving now the system $Ux = y$, whose augmented coefficient matrix is

$$\begin{bmatrix} 1 & 1 & 1 & 2 \\ 0 & -1 & -1 & -1 \\ 0 & 0 & 4 & 8 \end{bmatrix},$$

yields the following solution to the system given:

$$x_3 = 2, \quad x_2 = (-1 + x_3)/(-1) = -1, \; x_1 = 2 - x_3 - x_2 = 1.$$

b. The most fitting answer is the representation change technique.

3. Solving simultaneously the system with the three right-hand side vectors:

$$\begin{bmatrix} 1 & 1 & 1 & 1 & 0 & 0 \\ 2 & 1 & 1 & 0 & 1 & 0 \\ 1 & -1 & 3 & 0 & 0 & 1 \end{bmatrix} \begin{array}{l} \\ \text{row 2 - } \frac{2}{1}\text{row 1} \\ \text{row 3 - } \frac{1}{1}\text{row 1} \end{array}$$

$$\begin{bmatrix} 1 & 1 & 1 & 1 & 0 & 0 \\ 0 & -1 & -1 & -2 & 1 & 0 \\ 0 & -2 & 2 & -1 & 0 & 1 \end{bmatrix} \begin{array}{l} \\ \\ \text{row 3 - } \frac{-2}{-1}\text{row 1} \end{array}$$

$$\begin{bmatrix} 1 & 1 & 1 & 1 & 0 & 0 \\ 0 & -1 & -1 & -2 & 1 & 0 \\ 0 & 0 & 4 & 3 & -2 & 1 \end{bmatrix}$$

Solving the system with the first right-hand side column

$$\begin{bmatrix} 1 \\ -2 \\ 3 \end{bmatrix}$$

yields the following values of the first column of the inverse matrix:

$$\begin{bmatrix} -1 \\ \frac{5}{4} \\ \frac{3}{4} \end{bmatrix}.$$

Solving the system with the second right-hand side column

$$\begin{bmatrix} 0 \\ 1 \\ -2 \end{bmatrix}$$

yields the following values of the second column of the inverse matrix:

$$\begin{bmatrix} 1 \\ -\frac{1}{2} \\ -\frac{1}{2} \end{bmatrix}.$$

Solving the system with the third right-hand side column

$$\begin{bmatrix} 0 \\ 0 \\ 1 \end{bmatrix}$$

yields the following values of the third column of the inverse matrix:

$$\begin{bmatrix} 0 \\ -\frac{1}{4} \\ \frac{1}{4} \end{bmatrix}.$$

Thus, the inverse of the coefficient matrix is

$$\begin{bmatrix} -1 & 1 & 0 \\ \frac{5}{4} & -\frac{1}{2} & -\frac{1}{4} \\ \frac{3}{4} & -\frac{1}{2} & \frac{1}{4} \end{bmatrix},$$

which leads to the following solution to the original system

$$x = A^{-1}b = \begin{bmatrix} -1 & 1 & 0 \\ \frac{5}{4} & -\frac{1}{2} & -\frac{1}{4} \\ \frac{3}{4} & -\frac{1}{2} & \frac{1}{4} \end{bmatrix} \begin{bmatrix} 2 \\ 3 \\ 8 \end{bmatrix} = \begin{bmatrix} 1 \\ -1 \\ 2 \end{bmatrix}.$$

4. In general, the fact that $f_1(n) \in \Theta(n^3)$, $f_2(n) \in \Theta(n^3)$, and $f_3(n) \in \Theta(n^3)$ does not necessarily imply that $f_1(n) - f_2(n) + f_3(n) \in \Theta(n^3)$, because the coefficients of the highest third-degree terms can cancel each other. As a specific example, consider $f_1(n) = n^3 + n$, $f_2(n) = 2n^3$, and $f_3(n) = n^3$. Each of this functions is in $\Theta(n^3)$, but $f_1(n) - f_2(n) + f_3(n) = n \in \Theta(n)$.

5. **Algorithm** *GaussBackSub*$(A[1..n, 1..n+1])$
//Implements the backward substitution stage of Gaussian elimination
//by solving a given system with an upper-triangular coefficient matrix
//Input: Matrix $A[1..n, 1, ..n+1]$, with the first n columns in the upper-
//triangular form
//Output: A solution of the system of n linear equations in n unknowns
//whose coefficient matrix and right-hand side are the first n columns
//of A and its $(n+1)$st column, respectively
for $i \leftarrow n$ **downto** 1 **do**
    $temp \leftarrow 0.0$
    for $j \leftarrow n$ **downto** $i+1$
        $temp \leftarrow temp + A[i,j] * x[j]$
    $x[i] \leftarrow (A[i, n+1] - temp)/A[i,i]$
return x

The basic operation is multiplication of two numbers. The number of times it will be executed is given by the sum

$$\begin{aligned} M(n) &= \sum_{i=1}^{n} \sum_{j=i+1}^{n} 1 = \sum_{i=1}^{n} (n - (i+1) + 1) = \sum_{i=1}^{n} (n - i) \\ &= (n-1) + (n-2) + \cdots + 1 = \frac{(n-1)n}{2} \in \Theta(n^2). \end{aligned}$$

6. Let $D^{(G)}(n)$ and $M^{(G)}(n)$ be the numbers of divisions and multiplications made by *GaussElimination*, respectively. Using the count formula derived in Section 6.2, we obtain the following approximate counts:

$$D^{(G)}(n) = M^{(G)}(n) \approx \sum_{i=1}^{n-1} \sum_{j=i+1}^{n} \sum_{k=i}^{n+1} 1 \approx \frac{1}{3}n^3.$$

Let $D^{(BG)}(n)$ and $M^{(BG)}(n)$ be the numbers of divisions and multiplications made by *BetterGaussElimination*, respectively. We have the following approximations:

$$D^{(BG)}(n) \approx \sum_{i=1}^{n-1} \sum_{j=i+1}^{n} 1 \approx \frac{1}{2}n^2 \quad \text{and} \quad M^{(BG)}(n) = M^{(G)}(n) \approx \frac{1}{3}n^3.$$

Let c_d and c_m be the times of one division and of one multiplication, respectively. We can estimate the ratio of the running times of the two algorithms as follows:

$$\begin{aligned} \frac{T^{(G)}(n)}{T^{(BG)}(n)} &\approx \frac{c_d D^{(G)}(n) + c_m M^{(G)}(n)}{c_d D^{(BG)}(n) + c_m M^{(BG)}(n)} \approx \frac{c_d \frac{1}{3}n^3 + c_m \frac{1}{3}n^3}{c_d \frac{1}{2}n^2 + c_m \frac{1}{3}n^3} \\ &\approx \frac{c_d \frac{1}{3}n^3 + c_m \frac{1}{3}n^3}{c_m \frac{1}{3}n^3} = \frac{c_d + c_m}{c_m} = \frac{c_d}{c_m} + 1 = 4. \end{aligned}$$

7. a. The elimination stage should yield a 2-by-2 upper-triangular matrix with nonzero coefficients on its main diagonal.

   b. The elimination stage should yield a 2-by-2 matrix whose second row is $0 \;\; 0 \;\; \alpha$ where $\alpha \neq 0$.

   c. The elimination stage should yield a 2-by-2 matrix whose second row is $0 \;\; 0 \;\; 0$.

8. a. Solve the following system by the Gauss-Jordan method

$$\begin{aligned} x_1 + x_2 + x_3 &= 2 \\ 2x_1 + x_2 + x_3 &= 3 \\ x_1 - x_2 + 3x_3 &= 8 \end{aligned}$$

$$\begin{bmatrix} 1 & 1 & 1 & 2 \\ 2 & 1 & 1 & 3 \\ 1 & -1 & 3 & 8 \end{bmatrix} \begin{array}{l} \\ \text{row } 2 - \frac{2}{1}\text{row } 1 \\ \text{row } 3 - \frac{1}{1}\text{row } 1 \end{array} \begin{bmatrix} 1 & 1 & 1 & 2 \\ 0 & -1 & -1 & -1 \\ 0 & -2 & 2 & 6 \end{bmatrix} \begin{array}{l} \text{row } 1 - \frac{1}{-1}\text{row } 2 \\ \\ \text{row } 3 - \frac{-2}{-1}\text{row } 2 \end{array}$$

$$\begin{bmatrix} 1 & 0 & 0 & 1 \\ 0 & -1 & -1 & -1 \\ 0 & 0 & 4 & 8 \end{bmatrix} \begin{array}{l} \text{row } 1 - \frac{0}{4}\text{row } 3 \\ \text{row } 2 - \frac{-1}{4}\text{row } 3 \\ \\ \end{array} \begin{bmatrix} 1 & 0 & 0 & 1 \\ 0 & -1 & 0 & 1 \\ 0 & 0 & 4 & 8 \end{bmatrix}$$

We obtain the solution by dividing the right hand side values by the corresponding elements of the diagonal matrix:

$$x_1 = 1/1 = 1, \quad x_2 = 1/-1 = -1, \quad x_3 = 8/4 = 2.$$

b. The Gauss-Jordan method is also an example of an algorithm based on the instance simplification idea. The two algorithms differ in the kind of a simpler instance to which they transfer a given system: Gaussian elimination transforms a system to an equivalent system with an upper-triangular coefficient matrix whereas the Gauss-Jordan method transforms it to a system with a diagonal matrix.

c. Here is a basic pseudocode for the Gauss-Jordan elimination:

Algorithm *GaussJordan*($A[1..n, 1..n]$, $b[1..n]$)
//Applies Gaussian-Jordan elimination to matrix A of a system's
//coefficients, augmented with vector b of the system's right-hand sides
//Input: Matrix $A[1..n, 1, ..n]$ and column-vector $b[1..n]$
//Output: An equivalent diagonal matrix in place of A with the
//corresponding right-hand side values in its $(n+1)$st column
for $i \leftarrow 1$ **to** n **do** $A[i, n+1] \leftarrow b[i]$ //augment the matrix
for $i \leftarrow 1$ **to** n **do**
    for $j \leftarrow 1$ **to** n **do**
        if $j \neq i$
            $temp \leftarrow A[j, i]$ / $A[i, i]$ //assumes $A[i, i] \neq 0$
            for $k \leftarrow i$ **to** $n+1$ **do**
                $A[j, k] \leftarrow A[j, k] - A[i, k] * temp$

The number of multiplications made by the above algorithm can be computed as follows:

$$\begin{aligned}
M(n) &= \sum_{i=1}^{n}\sum_{\substack{j=1\\ j\neq i}}^{n}\sum_{k=i}^{n+1} 1 = \sum_{i=1}^{n}\sum_{\substack{j=1\\ j\neq i}}^{n}(n+1-i+1) = \sum_{i=1}^{n}\sum_{\substack{j=1\\ j\neq i}}^{n}(n+2-i) \\
&= \sum_{i=1}^{n}(n+2-i)(n-1) = (n-1)\sum_{i=1}^{n}(n+2-i) \\
&= (n-1)[(n+1)+n+\cdots+2] = (n-1)[(n+1)+n+\cdots+1-1] \\
&= (n-1)[\frac{(n+1)(n+2)}{2} - 1] = \frac{(n-1)n(n+3)}{2} \approx \frac{1}{2}n^3.
\end{aligned}$$

The total number of multiplications made in both elimination and backward substitution stages of the Gaussian elimination method is equal to

$$\frac{n(n-1)(2n+5)}{6} + \frac{(n-1)n}{2} = \frac{(n-1)n(n+4)}{3} \approx \frac{1}{3}n^3,$$

which is about 1.5 smaller than in the Gauss-Jordan method.

Note: The Gauss-Jordan method has an important advantage over Gaussian elimination: being more uniform, it is more suitable for efficient implementation on a parallel computer.

9. Since the time needed for computing the determinant of the system's coefficient matrix is about the same as the time needed for solving the system (or detecting that the system does not have a unique solution) by Gaussian elimination, computing the determinant of the coefficient matrix to check whether it is equal to zero is not a good idea from the algorithmic point of view.

10. a. Solve the following system by Cramer's rule:

$$\begin{aligned} x_1 + x_2 + x_3 &= 2 \\ 2x_1 + x_2 + x_3 &= 3 \\ x_1 - x_2 + 3x_3 &= 8 \end{aligned}$$

$$|A| = \begin{vmatrix} 1 & 1 & 1 \\ 2 & 1 & 1 \\ 1 & -1 & 3 \end{vmatrix} = 1 \cdot 1 \cdot 3 + 1 \cdot 1 \cdot 1 + 2 \cdot (-1) \cdot 1 - 1 \cdot 1 \cdot 1 - 2 \cdot 1 \cdot 3 - (-1) \cdot 1 \cdot 1 = -4,$$

$$|A_1| = \begin{vmatrix} 2 & 1 & 1 \\ 3 & 1 & 1 \\ 8 & -1 & 3 \end{vmatrix} = 2 \cdot 1 \cdot 3 + 1 \cdot 1 \cdot 8 + 3 \cdot (-1) \cdot 1 - 8 \cdot 1 \cdot 1 - 3 \cdot 1 \cdot 3 - (-1) \cdot 1 \cdot 2 = -4,$$

$$|A_2| = \begin{vmatrix} 1 & 2 & 1 \\ 2 & 3 & 1 \\ 1 & 8 & 3 \end{vmatrix} = 1 \cdot 3 \cdot 3 + 2 \cdot 1 \cdot 1 + 2 \cdot 8 \cdot 1 - 1 \cdot 3 \cdot 1 - 2 \cdot 2 \cdot 3 - 8 \cdot 1 \cdot 1 = 4,$$

$$|A_3| = \begin{vmatrix} 1 & 1 & 2 \\ 2 & 1 & 3 \\ 1 & -1 & 8 \end{vmatrix} = 1 \cdot 1 \cdot 8 + 1 \cdot 3 \cdot 1 + 2 \cdot (-1) \cdot 2 - 1 \cdot 1 \cdot 2 - 2 \cdot 1 \cdot 8 - (-1) \cdot 3 \cdot 1 = -8.$$

Hence,

$$x_1 = \frac{|A_1|}{|A|} = \frac{-4}{-4} = 1, \quad x_2 = \frac{|A_2|}{|A|} = \frac{4}{-4} = -1, \quad x_3 = \frac{|A_3|}{|A|} = \frac{-8}{-4} = 2.$$

b. Cramer's rule requires computing $n+1$ distinct determinants. If each of them is computed by applying Gaussian elimination, it will take about $n+1$ times longer than solving the system by Gaussian elimination. (The time for the backward substitution stage was not accounted for in the preceding argument because of its quadratic efficiency vs. cubic efficiency of the elimination stage.)

11. a. Any feasible state of the board can be described by an $n \times n$ binary matrix, in which the element in the ith row and jth column is equal to 1 if and only if the corresponding panel is lit. Let S and F be such matrices representing the initial and final (all-zeros) boards, respectively. The impact of toggling the panel at (i, j) on a board represented by a binary matrix M can be interpreted as the modulo-2 matrix addition $M + A_{ij}$, where A_{ij} is the matrix in which the only entries equal to 1 are those that are in the (i, j) and adjacent to it positions. For example, if M is a 3-by-3 all-ones matrix representing a 3-by-3 board of all-lit panels, then the impact of turning off the (2,2) panel can be represented as

$$M + A_{22} = \begin{bmatrix} 1 & 1 & 1 \\ 1 & 1 & 1 \\ 1 & 1 & 1 \end{bmatrix} + \begin{bmatrix} 0 & 1 & 0 \\ 1 & 1 & 1 \\ 0 & 1 & 0 \end{bmatrix} = \begin{bmatrix} 1 & 0 & 1 \\ 0 & 0 & 0 \\ 1 & 0 & 1 \end{bmatrix}.$$

Let x_{ij} is the number of times the (i, j) panel is toggled in a solution that transforms the board from a starting state S to a final state F. Since the ultimate impact of toggling this panel depends only on whether x_{ij} is even or odd, we can assume with no loss in generality that x_{ij} is either 0 or 1. Then a solution to the puzzle can be expressed by the matrix equation

$$S + \sum_{i,j=1}^{n} x_{ij} A_{ij} = F,$$

where all the operations are assumed to be performed modulo 2. Taking into account that $F = 0$, the all-zeros $n \times n$ matrix, the last equation is equivalent to

$$\sum_{i,j=1}^{n} x_{ij} A_{ij} = S.$$

(The last equation can also be interpreted as transforming the final all-zero board to the initial board S.)

Note: This solution follows Eric W. Weisstein et al. "Lights Out Puzzle" from MathWorld–A Wolfram Web Resource at http://mathworld.wolfram.com/LightsOutPuzzle.html

b. The system of linear equations for the instance in question (see part a) is

$$x_{11} \begin{bmatrix} 1 & 1 \\ 1 & 0 \end{bmatrix} + x_{12} \begin{bmatrix} 1 & 1 \\ 0 & 1 \end{bmatrix} + x_{21} \begin{bmatrix} 1 & 0 \\ 1 & 1 \end{bmatrix} + x_{22} \begin{bmatrix} 0 & 1 \\ 1 & 1 \end{bmatrix} = \begin{bmatrix} 1 & 1 \\ 1 & 1 \end{bmatrix}$$

or

$$\begin{aligned} 1 \cdot x_{11} + 1 \cdot x_{12} + 1 \cdot x_{21} + 0 \cdot x_{22} &= 1 \\ 1 \cdot x_{11} + 1 \cdot x_{12} + 0 \cdot x_{21} + 1 \cdot x_{22} &= 1 \\ 1 \cdot x_{11} + 0 \cdot x_{12} + 1 \cdot x_{21} + 1 \cdot x_{22} &= 1 \\ 0 \cdot x_{11} + 1 \cdot x_{12} + 1 \cdot x_{21} + 1 \cdot x_{22} &= 1. \end{aligned}$$

Solving this system in modulo-2 arithmetic by Gaussian elimination proceeds as follows:

$$\begin{bmatrix} 1 & 1 & 1 & 0 & 1 \\ 1 & 1 & 0 & 1 & 1 \\ 1 & 0 & 1 & 1 & 1 \\ 0 & 1 & 1 & 1 & 1 \end{bmatrix} \quad \begin{bmatrix} 1 & 1 & 1 & 0 & 1 \\ 0 & 0 & 1 & 1 & 0 \\ 0 & 1 & 0 & 1 & 0 \\ 0 & 1 & 1 & 1 & 1 \end{bmatrix} \quad \begin{bmatrix} 1 & 1 & 1 & 0 & 1 \\ 0 & 1 & 0 & 1 & 0 \\ 0 & 0 & 1 & 1 & 0 \\ 0 & 1 & 1 & 1 & 1 \end{bmatrix}$$

$$\begin{bmatrix} 1 & 1 & 1 & 0 & 1 \\ 0 & 1 & 0 & 1 & 0 \\ 0 & 0 & 1 & 1 & 0 \\ 0 & 0 & 1 & 0 & 1 \end{bmatrix} \quad \begin{bmatrix} 1 & 1 & 1 & 0 & 1 \\ 0 & 1 & 0 & 1 & 0 \\ 0 & 0 & 1 & 1 & 0 \\ 0 & 0 & 0 & 1 & 1 \end{bmatrix}.$$

The backward substitutions yield the solution: $x_{11} = 1$, $x_{12} = 1$, $x_{21} = 1$, $x_{22} = 1$, i.e., each of the four panel switches should be toggled once (in any order).

c. The solution to this instance of the puzzle is $x_{11} = x_{13} = x_{22} = x_{31} = x_{33} = 1$ (with all the other components being 0).

Exercises 6.3

1.

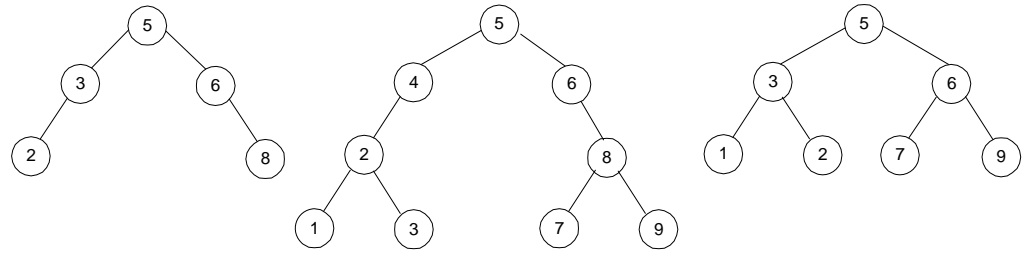

Which of the following binary trees are AVL trees?

(a) (b) (c)

2. a. For $n = 1, 2, 3, 4$, and 5, draw all the binary trees with n nodes that satisfy the balance requirement of AVL trees.

   b. Draw a binary tree of height 4 that can be an AVL tree and has the smallest number of nodes among all such trees.

3. Draw diagrams of the single L-rotation and of the double RL-rotation in their general form.

4. For each of the following lists, construct an AVL tree by inserting their elements successively, starting with the empty tree.

   a. 1, 2, 3, 4, 5, 6

   b. 6, 5, 4, 3, 2, 1

   c. 3, 6, 5, 1, 2, 4

5. a. For an AVL tree containing real numbers, design an algorithm for computing the range (i.e., the difference between the largest and smallest numbers in the tree) and determine its worst-case efficiency.

   b.▷ True or false: The smallest and the largest keys in an AVL tree can always be found on either the last level or the next-to-last level?

6. Write a program for constructing an AVL tree for a given list of n distinct integers.

7. a. Construct a 2-3 tree for the list C, O, M, P, U, T, I, N, G. Use the alphabetical order of the letters and insert them successively starting with the empty tree.

   b. Assuming that the probabilities of searching for each of the keys (i.e., the letters) are the same, find the largest number and the average number of key comparisons for successful searches in this tree.

8. Let T_B and $T_{2\text{-}3}$ be, respectively, a classical binary search tree and a 2-3 tree constructed for the same list of keys inserted in the corresponding trees in the same order. True or false: Searching for the same key in $T_{2\text{-}3}$ always takes fewer or the same number of key comparisons as searching in T_B?

9. For a 2-3 tree containing real numbers, design an algorithm for computing the range (i.e., the difference between the largest and smallest numbers in the tree) and determine its worst-case efficiency.

10. Write a program for constructing a 2-3 tree for a given list of n integers.

Hints to Exercises 6.3

1. Use the definition of AVL trees. Do not forget that an AVL tree is a special case of a binary search tree.

2. For both questions, it is easier to construct the required trees bottom up, i.e., for smaller values of n first.

3. The single L-rotation and the double RL-rotation are the mirror images of the single R-rotation and the double LR-rotation, whose diagrams can be found in the section.

4. Insert the keys one after another doing appropriate rotations the way it was done in the section's example.

5. a. An efficient algorithm immediately follows from the definition of the binary search tree of which the AVL tree is a special case.

   b. The correct answer is opposite to the one that immediately comes to mind.

6. n/a

7. a. Trace the algorithm for the input given (see Figure 6.8 for an example).

   b. Keep in mind that the number of key comparisons made in searching for a key in a 2-3 tree depends not only on its node's depth but also whether the key is the first or second one in the node.

8. False; find a simple counterexample.

9. Where will the smallest and largest keys be located?

10. n/a

Solutions to Exercises 6.3

1. Only (a) is an AVL tree; (b) has a node (in fact, there are two of them: 4 and 6) that violates the balance requirement; (c) is not a binary search tree because 2 is in the right subtree of 3 (and 7 is in the left subtree of 6).

2.

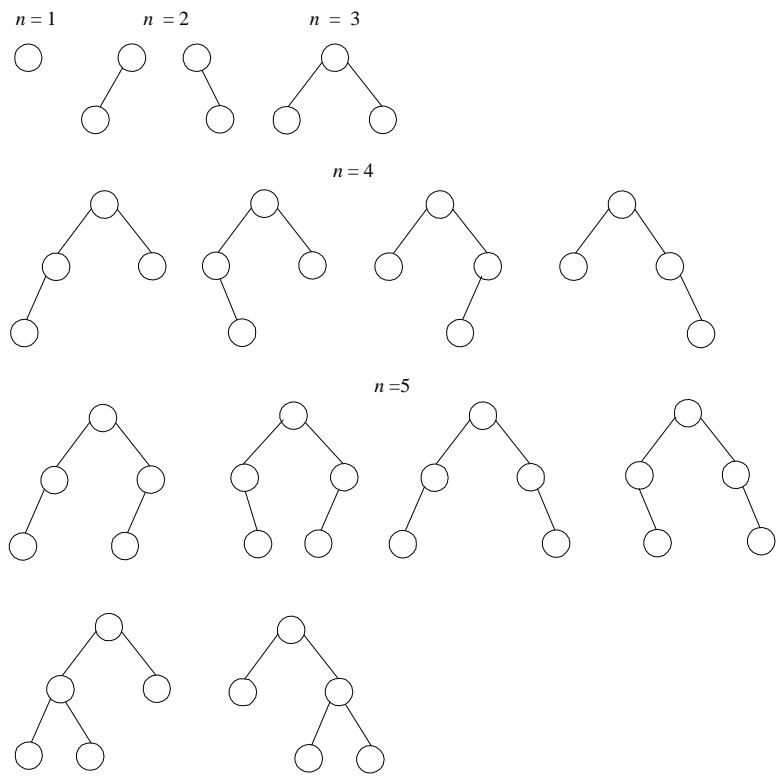

a . Here are all the binary trees with n nodes (for $n = 1, 2, 3, 4$, and 5) that satisfy the balance requirement of AVL trees.

b.

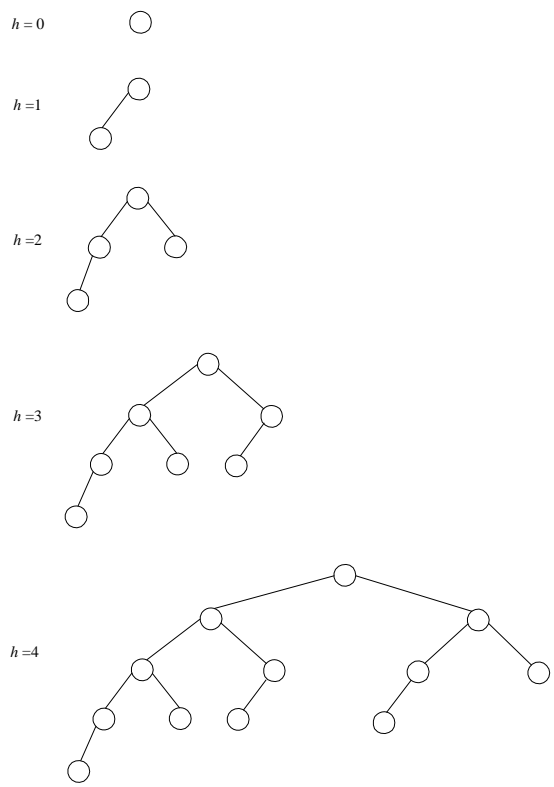

A minimal AVL tree (i.e., a tree with the smallest number of nodes) of height 4 must have its left and right subtrees being minimal AVL trees of heights 3 and 2. Following the same recursive logic further, we will find, as one of the possible examples, the following tree with 12 nodes built bottom up:

3. a.

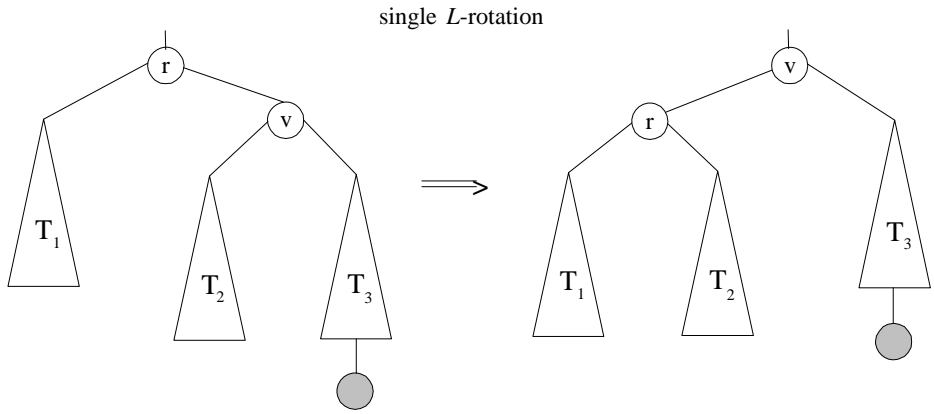

Here is a diagram of the single L-rotation in its general form:

b.

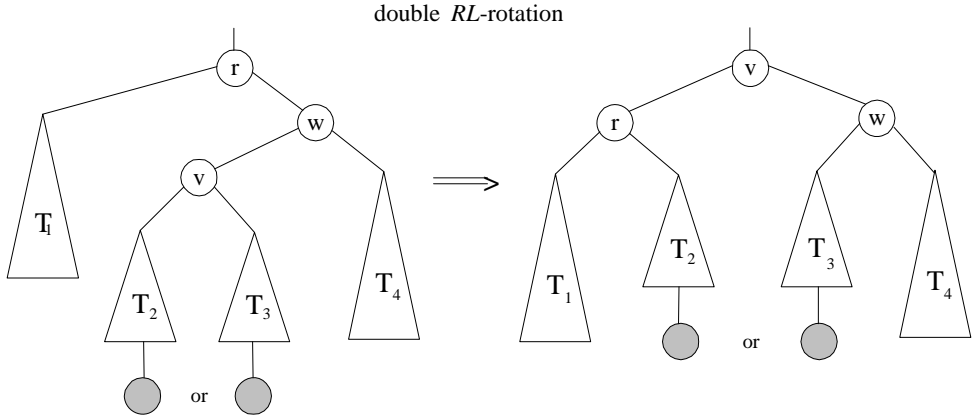

Here is a diagram of the double RL-rotation in its general form:

4. a.

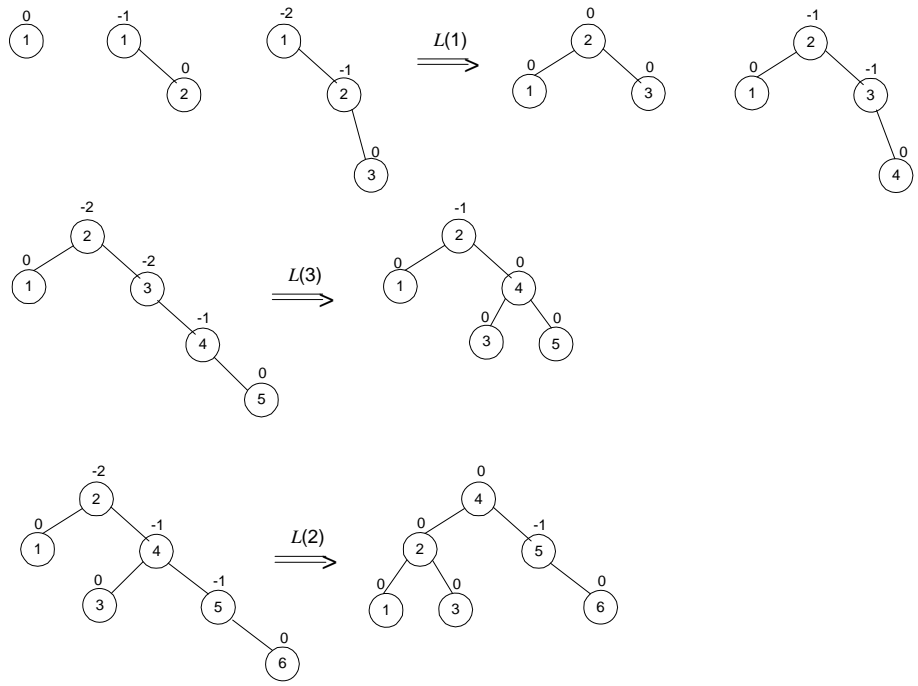

Construct an AVL tree for the list 1, 2, 3, 4, 5, 6.

b.

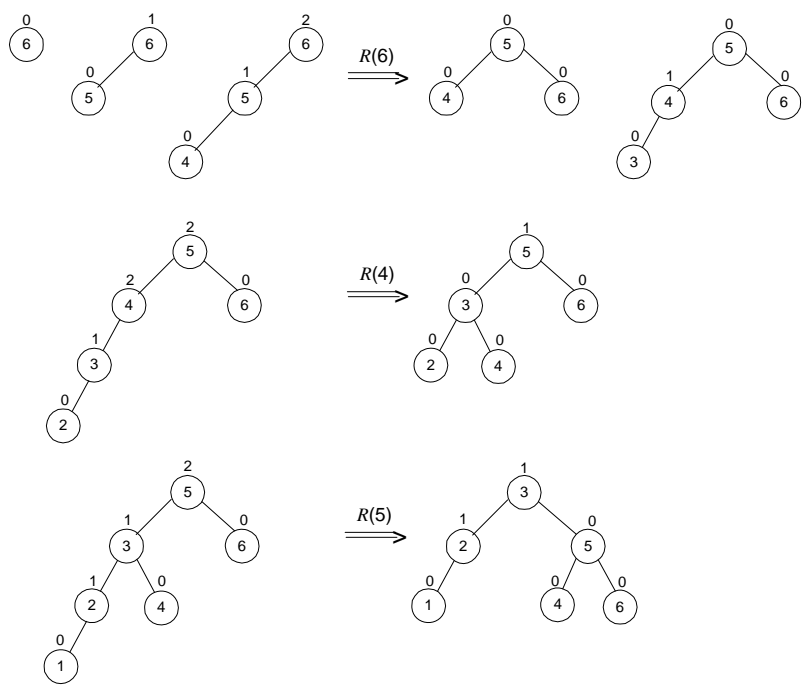

Construct an AVL tree for the list 6, 5, 4, 3, 2, 1.

c.

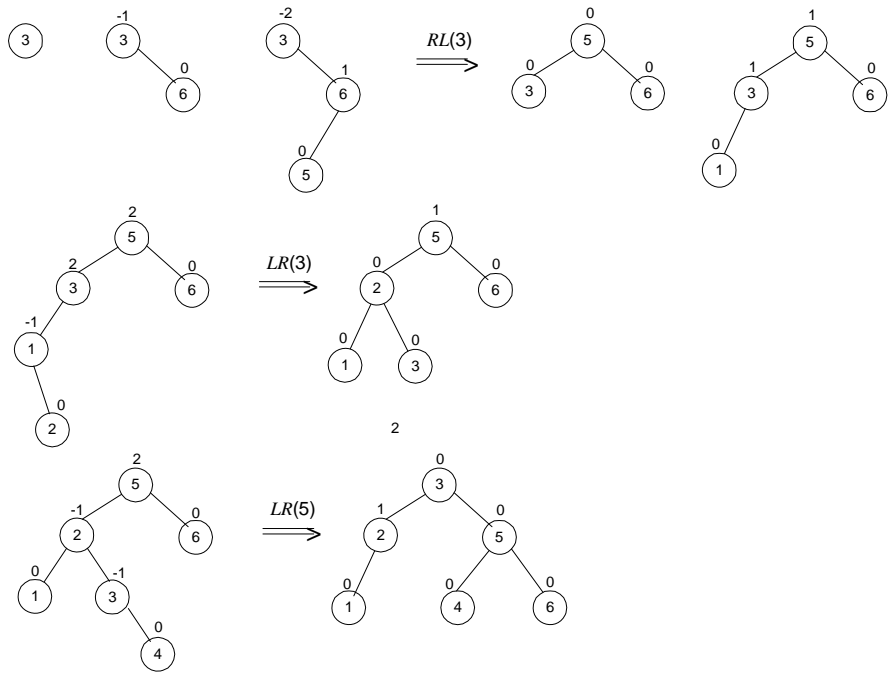

Construct an AVL tree for the list 3, 6, 5, 1, 2, 4.

5. a. The simple and efficient algorithm is based on the fact that the smallest and largest keys in a binary search tree are in the leftmost and rightmost nodes of the tree, respectively. Therefore, the smallest key can be found by starting at the root and following the chain of left pointers until a node with the null left pointer is reached: its key is the smallest one in the tree. Similarly, the largest key can be obtained by following the chain of the right pointers. Finally, the range is computed as the difference between the largest and smallest keys found.

In the worst case, the leftmost and rightmost nodes will be on the last level of the tree. Hence, the worst-case efficiency will be in $\Theta(\log n) + \Theta(\log n) + \Theta(1) = \Theta(\log n)$.

b.

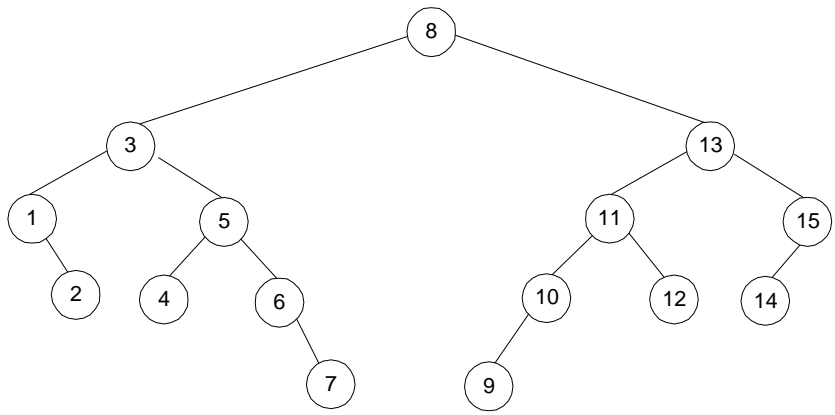

False. Here is a counterexample in which neither the smallest nor the largest keys are on the last, or the next-to-last, level of an AVL tree:

6. n/a

7. a.

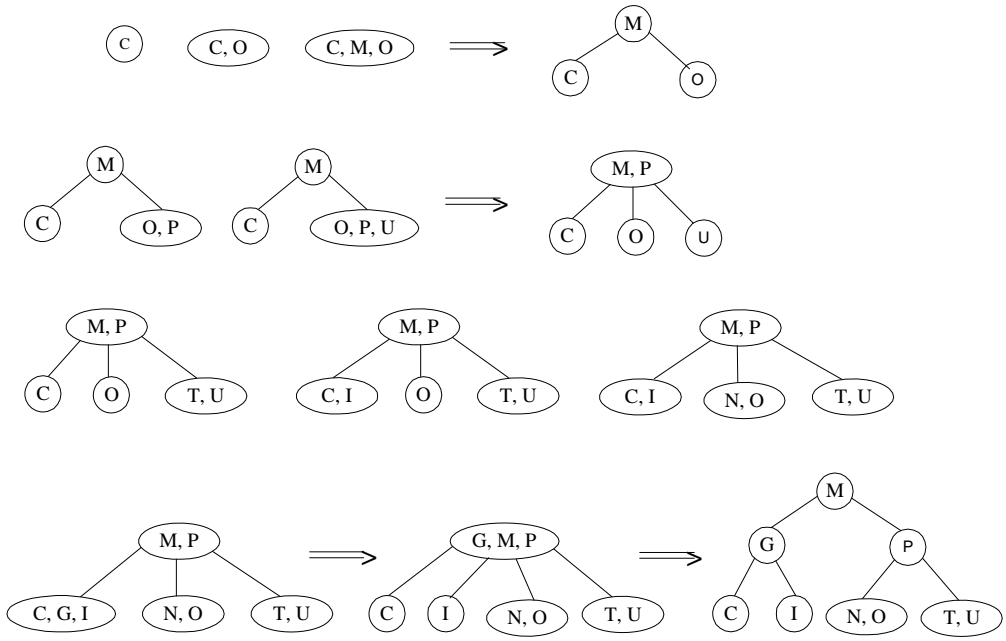

Construct a 2-3 tree for the list C, O, M, P, U, T, I, N, G.

b. The largest number of key comparisons in a successful search will be in the searches for O and U; it will be equal to 4. The average number of key comparisons will be given by the following expression:

$$\tfrac{1}{9}C(\mathrm{C}) + \tfrac{1}{9}C(\mathrm{O}) + \tfrac{1}{9}C(\mathrm{M}) + \tfrac{1}{9}C(\mathrm{P}) + \tfrac{1}{9}C(\mathrm{U}) + \tfrac{1}{9}C(\mathrm{T}) + \tfrac{1}{9}C(\mathrm{I}) + \tfrac{1}{9}C(\mathrm{N}) + \tfrac{1}{9}C(\mathrm{G})$$
$$= \tfrac{1}{9}\cdot 3 + \tfrac{1}{9}\cdot 4 + \tfrac{1}{9}\cdot 1 + \tfrac{1}{9}\cdot 2 + \tfrac{1}{9}\cdot 4 + \tfrac{1}{9}\cdot 3 + \tfrac{1}{9}\cdot 3 + \tfrac{1}{9}\cdot 3 + \tfrac{1}{9}\cdot 2 = \tfrac{25}{9} \approx 2.8.$$

8. False. Consider the list B, A. Searching for B in the binary search tree requires 1 comparison while searching for B in the 2-3 tree requires 2 comparisons.

9. The smallest and largest keys in a 2-3 tree are the first key in the leftmost leaf and the second key in the rightmost leaf, respectively. So searching for them requires following the chain of the leftmost pointers from the root to the leaf and of the rightmost pointers from the root to the leaf. Since the height of a 2-3 tree is always in $\Theta(\log n)$, the time efficiency of the algorithm for all cases is in $\Theta(\log n) + \Theta(\log n) + \Theta(1) = \Theta(\log n)$.

10. n/a

Exercises 6.4

1. a. Construct a heap for the list 1, 8, 6, 5, 3, 7, 4 by the bottom-up algorithm.

   b. Construct a heap for the list 1, 8, 6, 5, 3, 7, 4 by successive key insertions (top-down algorithm).

   c. Is it always true that the bottom-up and top-down algorithms yield the same heap for the same input?

2. Outline an algorithm for checking whether an array $H[1..n]$ is a heap and determine its time efficiency.

3. a. Find the minimum and the maximum number of keys that a heap of height h can contain.

   b.▷ Prove that the height of a heap with n nodes is equal to $\lfloor \log_2 n \rfloor$.

4. ▷ Prove the following equation used in Section 6.4:

$$\sum_{i=0}^{h-1} 2(h-i)2^i = 2(n - \log_2(n+1)) \quad \text{where } n = 2^{h+1} - 1.$$

5. a. Design an efficient algorithm for finding and deleting an element of the smallest value in a heap and determine its time efficiency.

   b. Design an efficient algorithm for finding and deleting an element of a given value v in a heap H and determine its time efficiency

6. Indicate the time efficiency classes of the three main operations of the priority queue implemented as

   (a) an unsorted array.
   (b) a sorted array.
   (c) a binary search tree.
   (d) an AVL tree.
   (e) a heap.

7. Sort the following lists by heapsort by using the array representation of heaps.

   a. 1, 2, 3, 4, 5 (in increasing order)

   b. 5, 4, 3, 2, 1 (in increasing order)

   c. S, O, R, T, I, N, G (in alphabetical order)

8. Is heapsort a stable sorting algorithm?

9. What variety of the transform-and-conquer technique does heapsort represent?

10. Which sorting algorithm other than heapsort uses a priority queue?

11. Implement three advanced sorting algorithms—mergesort, quicksort, and heapsort—in the language of your choice and investigate their performance on arrays of sizes $n = 10^2$, 10^3, 10^4, 10^5, and 10^6. For each of these sizes consider:

    a. randomly generated files of integers in the range $[1..n]$.

    b. increasing files of integers $1, 2, ..., n$.

    c. decreasing files of integers n, $n-1, ..., 1$.

12. *Spaghetti sort* Imagine a handful of uncooked spaghetti, individual rods whose lengths represent numbers that need to be sorted.

    a. Outline a "spaghetti sort"—a sorting algorithm that takes advantage of this unorthodox representation.

    b. What does this example of computer science folklore (see [Dew93]) have to do with the topic of this chapter in general and heapsort in particular?

Hints to Exercises 6.4

1. a. Trace the two algorithms outlined in the text on the inputs given.

   b. Trace the two algorithms outlined in the text on the inputs given.

   c. A mathematical fact may not be established by checking its validity for a few examples.

2. For a heap represented by an array, only the parental dominance requirement needs to be checked.

3. a. What structure does a complete tree of height h with the maximum number of nodes have? What about a complete tree with the minimum number of nodes?

   b. Use the results established in part (a).

4. First, express the right-hand side as a function of h. Then, prove the obtained equality by either using the formula for the sum $\sum i2^i$ given in Appendix A or by mathematical induction on h.

5. a. Where in a heap should one look for its smallest element?

   b. Deleting an arbitrary element of a heap can be done by generalizing the algorithm for deleting its root.

6. Fill in a table with the time efficiency classes of efficient implementations of the three operations: finding the largest element, finding and deleting the largest element, and adding a new element.

7. Trace the algorithm on the inputs given (see Figure 6.14 for an example).

8. As a rule, sorting algorithms that can exchange far-apart elements are not stable.

9. One can claim that the answers are different for the two principal representations of heaps.

10. This algorithm is less efficient than heapsort because it uses the array rather than the heap to implement the priority queue.

11. n/a

12. Pick the spaghetti rods up in a bundle and place them end down (i.e., vertically) onto a tabletop.

Solutions to Exercises 6.4

1. a. Constructing a heap for the list 1, 8, 6, 5, 3, 7, 4 by the bottom-up algorithm (a root of a subtree being heapified is shown in bold):

1	8	**6**	5	3	7	4	$\Rightarrow$	1	8	7	5	3	6	4
1	**8**	7	5	3	6	4								
1	8	7	5	3	6	4	$\Rightarrow$	8	5	7	1	3	6	4

b. Constructing a heap for the list 1, 8, 6, 5, 3, 7, 4 by the top-down algorithm (a new element being inserted into a heap is shown in bold):

1													
1	**8**						$\Rightarrow$	8	1				
8	1	**6**											
8	1	6	**5**				$\Rightarrow$	8	5	6	1		
8	5	6	1	**3**									
8	5	6	1	3	**7**		$\Rightarrow$	8	5	7	1	3	6
8	5	7	1	3	6	**4**							

c. False. Although for the input to questions (a) and (b) the constructed heaps are the same, in general, it may not be the case. For example, for the input 1, 2, 3, the bottom-up algorithm yields 3, 2, 1 while the top-down algorithm yields 3, 1, 2.

2. For $i = 1, 2, ..., \lfloor n/2 \rfloor$, check whether

$$H[i] \geq \max\{H[2i],\ H[2i+1]\}.$$

(Of course, if $2i + 1 > n$, just $H[i] \geq H[2i]$ needs to be satisfied.) If the inequality doesn't hold for some i, stop—the array is not a heap; if it holds for every $i = 1, 2, ..., \lfloor n/2 \rfloor$, the array is a heap.

Since the algorithm makes up to $2\lfloor n/2 \rfloor$ key comparisons, its time efficiency is in $O(n)$.

3. a. A complete binary tree of height h with the minimum number of nodes has the maximum number of nodes on levels 0 through $h-1$ and one node on the last level. The total number of nodes in such a tree is

$$n_{\min}(h) = \sum_{i=0}^{h-1} 2^i + 1 = (2^h - 1) + 1 = 2^h.$$

A complete binary tree of height h with the maximum number of nodes has the maximum number of nodes on levels 0 through h. The total

number of nodes in such a tree is

$$n_{\max}(h) = \sum_{i=0}^{h} 2^i = 2^{h+1} - 1.$$

b. The results established in part (a) imply that for any heap with n nodes and height h

$$2^h \leq n < 2^{h+1}.$$

Taking logarithms to base 2 yields

$$h \leq \log_2 n < h + 1.$$

This means that h is the largest integer not exceeding $\log_2 n$, i.e., $h = \lfloor \log_2 n \rfloor$.

4. We are asked to prove that $\sum_{i=0}^{h-1} 2(h-i)2^i = 2(n - \log_2(n+1))$ where $n = 2^{h+1} - 1$.

For $n = 2^{h+1} - 1$, the right-hand side of the equality in question becomes

$$2(2^{h+1} - 1 - \log_2(2^{h+1} - 1 + 1)) = 2(2^{h+1} - 1 - (h+1)) = 2(2^{h+1} - h - 2).$$

Using the formula $\sum_{i=1}^{h-1} i2^i = (h-2)2^h + 2$ (see Appendix A), the left-hand side can be simplified as follows:

$$\begin{aligned}\sum_{i=0}^{h-1} 2(h-i)2^i = 2\sum_{i=0}^{h-1}(h-i)2^i &= 2[\sum_{i=0}^{h-1} h2^i - \sum_{i=0}^{h-1} i2^i] \\ &= 2[h(2^h - 1) - (h-2)2^h - 2] \\ = 2(h2^h - h - h2^h + 2^{h+1} - 2) &= 2(2^{h+1} - h - 2).\end{aligned}$$

5. a. The parental dominance requirement implies that we can always find the smallest element of a heap $H[1..n]$ among its leaf positions, i.e., among $H[\lfloor n/2 \rfloor + 1], ..H[n]$. (One can easily prove this assertion by contradiction.) Therefore, we can find the smallest element by simply scanning sequentially the second half of the array H. Deleting this element can be done by exchanging the found element with the last element $H[n]$, decreasing the heap's size by one, and then, if necessary, sifting up the former $H[n]$ from its new position until it is not larger than its parent.

The time efficiency of searching for the smallest element in the second half of the array is in $\Theta(n)$; the time efficiency of deleting it after it has

been found is in $\Theta(1) + \Theta(1) + O(\log n) = O(\log n)$.

b. Searching for v by sequential search in $H[1..n]$ takes care of the searching part of the question. Assuming that the first matching element is found in position i, the deletion of $H[i]$ can be done with the following three-part procedure (which is similar to the ones used for deleting the root and the smallest element): First, exchange $H[i]$ with $H[n]$; second, decrease n by 1; third, heapify the structure by sifting the former $H[n]$ either up or down depending on whether it is larger than its new parent or smaller than the larger of its new children, respectively.

The time efficiency of searching for an element of a given value is in $O(n)$; the time efficiency of deleting it after it has been found is in $\Theta(1)+\Theta(1)+O(\log n) = O(\log n)$.

6. The entries in the table are the efficiency classes for the tree operations of the priority queue ADT: find the value of the largest element, find and delete the largest element, and add a new element of value v:

	Unsorted array	Sorted array	Binary search tree	AVL tree	Heap
FindMax	$\Theta(n)$	$\Theta(1)$	$O(n)$	$O(\log n)$	$\Theta(1)$
DeleteMax	$\Theta(n)$	$\Theta(1)$	$O(n)$	$O(\log n)$	$O(\log n)$
Add(v)	$\Theta(1)$	$O(n)$	$O(n)$	$O(\log n)$	$O(\log n)$

7. a. Sort 1, 2, 3, 4, 5 by heapsort

Heap Construction

1	**2**	3	4	5
1	5	3	4	2
1	5	3	4	2
5	4	3	1	2

Maximum Deletions

5	4	3	1	2
2	4	3	1 |	**5**
4	2	3	1	
1	2	3 |	**4**	
3	2	1		
1	2 |	**3**		
2	1			
1 |	**2**			
1				

b. Sort 5, 4, 3, 2, 1 (in increasing order) by heapsort

Heap Construction

5	**4**	3	2	1
5	4	3	2	1

Maximum Deletions

5	4	3	2	1
1	4	3	2 |	**5**
4	2	3	1	
1	2	3 |	**4**	
3	2	1		
1	2 |	**3**		
2	1			
1 |	**2**			
1				

c. Sort S, O, R, T, I, N, G (in alphabetic order) by heapsort

Heap Construction

1	2	3	4	5	6	7
S	O	**R**	T	I	N	G
S	**O**	R	T	I	N	G
S	T	R	O	I	N	G
S	T	R	O	I	N	G
T	S	R	O	I	N	G

Maximum Deletions

1	2	3	4	5	6	7
T	S	R	O	I	N	G
G	S	R	O	I	N |	**T**
S	O	R	G	I	N	
N	O	R	G	I |	**S**	
R	O	N	G	I		
I	O	N	G |	**R**		
O	I	N	G			
G	I	N |	**O**			
N	I	G				
G	I |	**N**				
I	G					
G |	**I**					
G						

8. Heapsort is not stable. For example, it sorts $1'$, $1''$ into $1''$, $1'$.

9. If the heap is thought of as a tree, heapsort should be considered a representation-change algorithm; if the heap is thought of as an array with a special property, heapsort should be considered an instance-simplification algorithm.

10. The answer is selection sort. Note that selection sort is less efficient than heapsort because it uses the array, which is an inferior (to the heap) structure for implementing the priority queue.

11. n/a

12. a. After the bunch of spaghetti rods is put in a vertical position on a tabletop, repeatedly take the tallest rod among the remaining ones out until no more rods are left. This will sort the rods in decreasing order of their lengths.

    b. The method shares with heapsort its principal idea: represent the items to be sorted in a way that makes finding and deleting the largest item a simple task. From a more general perspective, the spaghetti sort is an example, albeit a rather exotic one, of a representation-change algorithm.

Exercises 6.5

1. Consider the following brute-force algorithm for evaluating a polynomial.

   Algorithm *BruteForcePolynomialEvaluation*($P[0..n]$, x)
   //Computes the value of polynomial P at a given point x
   //by the "highest to lowest term" brute-force algorithm
   //Input: An array $P[0..n]$ of the coefficients of a polynomial of degree n,
   // stored from the lowest to the highest and a number x
   //Output: The value of the polynomial at the point x
   $p \leftarrow 0.0$
   for $i \leftarrow n$ **downto** 0 **do**
   $\quad power \leftarrow 1$
   $\quad$ **for** $j \leftarrow 1$ **to** i **do**
   $\quad\quad power \leftarrow power * x$
   $\quad p \leftarrow p + P[i] * power$
   return p

   Find the total number of multiplications and the total number of additions made by this algorithm.

2. Write pseudocode for the brute-force polynomial evaluation that stems from substituting a given value of the variable into the polynomial's formula and evaluating it from the lowest term to the highest one. Determine the number of multiplications and the number of additions made by this algorithm.

3. a. Estimate how much faster Horner's rule is compared to the "lowest-to-highest term" brute-force algorithm of Problem 2 if (i) the time of one multiplication is significantly larger than the time of one addition; (ii) the time of one multiplication is about the same as the time of one addition.

   b. Is Horner's rule more time efficient at the expense of being less space efficient than the brute-force algorithm?

4. a. Apply Horner's rule to evaluate the polynomial

   $$p(x) = 3x^4 - x^3 + 2x + 5 \text{ at } x = -2.$$

   b. Use the results of the above application of Horner's rule to find the quotient and remainder of the division of $p(x)$ by $x + 2$.

5. Apply Horner's rule to convert 110100101 from binary to decimal.

6. Compare the number of multiplications and additions/subtractions needed by the "long division" of a polynomial $p(x) = a_n x^n + a_{n-1}x^{n-1} + \cdots + a_0$ by $x - c$, where c is some constant, with the number of these operations in the "synthetic division."

7. a. Apply the left-to-right binary exponentiation algorithm to compute a^{17}.

   b. Is it possible to extend the left-to-right binary exponentiation algorithm to work for every nonnegative integer exponent?

8. Apply the right-to-left binary exponentiation algorithm to compute a^{17}.

9. Design a nonrecursive algorithm for computing a^n that mimics the right-to-left binary exponentiation but does not explicitly use the binary representation of n.

10. Is it a good idea to use a general-purpose polynomial evaluation algorithm such as Horner's rule to evaluate the polynomial $p(x) = x^n + x^{n-1} + \cdots + x + 1$?

11. According to the corollary of the Fundamental Theorem of Algebra, every polynomial

$$p(x) = a_n x^n + a_{n-1} x^{n-1} + \cdots + a_0$$

    can be represented in the form

$$p(x) = a_n (x - x_1)(x - x_2) \cdots (x - x_n)$$

    where $x_1, ..., x_n$ are the roots of the polynomial (generally, complex and not necessarily distinct). Discuss which of the two representations is more convenient for each of the following operations:

    a. Polynomial evaluation at a given point

    b. Addition of two polynomials

    c. Multiplication of two polynomials

12. ► *Polynomial interpolation* Given a set of n data points (x_i, y_i) where no two x_i are the same, find a polynomial $p(x)$ of degree at most $n - 1$ such that $p(x_i) = y_i$ for every $i = 1, 2, ..., n$.

Hints to Exercises 6.5

1. Set up a sum and simplify it by using the standard formulas and rules for sum manipulation. Do not forget to include the multiplications outside the inner loop.

2. Take advantage of the fact that the value of x^i can be easily computed from the previously computed x^{i-1}.

3. a. Use the formulas for the number of multiplications (and additions) for both algorithms.

   b. Does Horner's rule use any extra memory?

4. Apply Horner's rule to the instance given the same way it is applied to another one in the section.

5. Compute $p(2)$ where $p(x) = x^8 + x^7 + x^5 + x^2 + 1$.

6. If you implement the algorithm for long division by $x - c$ efficiently, the answer might surprise you.

7. a. Trace the left-to-right binary exponentiation algorithm on the instance given the same way it is done for another instance in the section.

   b. The answer is "yes": the algorithm can be extended to work for the zero exponent as well. How?

8. Trace the right-to-left binary exponentiation algorithm on the instance given the same way it is done for another instance in the section.

9. Compute and use the binary digits of n "on the fly."

10. Use a formula for the sum of the terms of this special kind of a polynomial.

11. Compare the number of operations needed to implement the task in question.

12. Although there exists exactly one such polynomial, there are several different ways to represent it. You may want to generalize *Lagrange's interpolation formula* for $n = 2$:

$$p(x) = y_1 \frac{x - x_2}{x_1 - x_2} + y_2 \frac{x - x_1}{x_2 - x_1}$$

Solutions to Exercises 6.5

1. The total number of multiplications made by the algorithm can be computed as follows:

$$M(n) = \sum_{i=0}^{n}(\sum_{j=1}^{i} 1 + 1) = \sum_{i=0}^{n}(i+1) = \sum_{i=0}^{n} i + \sum_{i=0}^{n} 1$$
$$= \frac{n(n+1)}{2} + (n+1) = \frac{(n+1)(n+2)}{2} \in \Theta(n^2).$$

The number of additions is obtained as

$$A(n) = \sum_{i=0}^{n} 1 = n + 1.$$

2. **Algorithm** *BetterBruteForcePolynomialEvaluation*($P[0..n]$, x)
//Computes the value of polynomial P at a given point x
//by the "lowest-to-highest term" algorithm
//Input: Array $P[0..n]$ of the coefficients of a polynomial of degree n,
// from the lowest to the highest and a number x
//Output: The value of the polynomial at the point x
$p \leftarrow P[0]$; $power \leftarrow 1$
for $i \leftarrow 1$ **to** n **do**
    $power \leftarrow power * x$
    $p \leftarrow p + P[i] * power$
return p

The number of multiplications made by this algorithm is

$$M(n) = \sum_{i=1}^{n} 2 = 2n.$$

The number of additions is

$$A(n) = \sum_{i=1}^{n} 1 = n.$$

3. a. If only multiplications need to be taken into account, Horner's rule will be about twice as fast because it makes just n multiplications vs. $2n$ multiplications required by the other algorithm. If one addition takes about the same amount of time as one multiplication, then Horner's rule will be about $(2n + n)/(n + n) = 1.5$ times faster.

b. The answer is no, because Horner's rule doesn't use any extra memory.

4. a. Evaluate $p(x) = 3x^4 - x^3 + 2x + 5$ at $x = -2$.

coefficients	3	-1	0	2	5
$x = -2$	3	(-2)·3+(-1)= -7	(-2)·(-7)+0=14	(-2)·14+2= -26	(-2)·(-26)+5=57

b. The quotient and the remainder of the division of $3x^4 - x^3 + 2x + 5$ by $x + 2$ are $3x^3 - 7x^2 + 14x - 26$ and 57, respectively.

5. Applying Horner's rule to compute $p(2)$ where $p(x) = x^8 + x^7 + x^5 + x^2 + 1$ yields

coefficients	1	1	0	1	0	0	1	0	1
$x = 2$	1	3	6	13	26	52	105	210	421

Thus, $110100101_2 = 421_{10}$.

6. The long division by $x - c$ is done as illustrated below

$$
\begin{array}{r|l}
 & a_n x^{n-1} + \ldots \\
\hline
x - c & a_n x^n + a_{n-1} x^{n-1} \qquad + \cdots + a_1 x + a_0 \\
 & {}^{-}a_n x^n - c a_n x^{n-1} \\
\hline
 & \qquad (ca_n + a_{n-1}) x^{n-1} + \cdots + a_1 x + a_0
\end{array}
$$

This clearly demonstrates that the first iteration—the one needed to get rid of the leading term $a_n x^n$—requires one multiplication (to get ca_n) and one addition (to add a_{n-1}). After this iteration is repeated $n - 1$ more times, the total number of multiplications and the total number of additions will be n each—exactly the same number of operations needed by Horner's rule. (In fact, it does exactly the same computations as Horner's algorithm would do in computing the value of the polynomial at $x = c$.) Thus, the long division, though much more cumbersome than the synthetic division for hand-and-pencil computations, is actually not less time efficient from the algorithmic point of view.

7. a. Compute a^{17} by the left-to-right binary exponentiation algorithm. Here, $n = 17 = 10001_2$. So, we have the following table filled left-to-right:

binary digits of n	1	0	0	0	1
product accumulator	a	a^2	$(a^2)^2 = a^4$	$(a^4)^2 = a^8$	$(a^8)^2 \cdot a = a^{17}$

b. Algorithm *LeftRightBinaryExponentiation* will work correctly for $n = 0$ if the variable *product* is initialized to 1 (instead of a) and the loop starts with I (instead of $I - 1$).

8. Compute a^{17} by the right-to-left binary exponentiation algorithm.
Here, $n = 17 = 10001_2$. So, we have the following table filled right-to-left:

1	0	0	0	1	binary digits of n
a^{16}	a^8	a^4	a^2	a	terms a^{2^i}
$a \cdot a^{16} = a^{17}$				a	product accumulator

9. **Algorithm** *ImplicitBinaryExponentiation*(a, n)
//Computes a^n by the implicit right-to-left binary exponentiation
//Input: A number a and a nonnegative integer n
//Output: The value of a^n
$product \leftarrow 1$; $term \leftarrow a$
while $n \neq 0$ **do**
  $b \leftarrow n \bmod 2$; $n \leftarrow \lfloor n/2 \rfloor$
  if $b = 1$
    $product \leftarrow product * term$
  $term \leftarrow term * term$
return *product*

10. Since the polynomial's terms form a geometric series,

$$p(x) = x^n + x^{n-1} + \cdots + x + 1 = \begin{cases} \frac{x^{n+1}-1}{x-1} & \text{if } x \neq 1 \\ n+1 & \text{if } x = 1 \end{cases}$$

Its value can be computed faster than with Horner's rule by computing the right-hand side formula with an efficient exponentiation algorithm for evaluating x^{n+1}.

11. a. With Horner's rule, we can evaluate a polynomial in its coefficient form with n multiplications and n additions. The direct substitution of the x value in the factorized form requires the same number of operations, although these may be operations on complex numbers even for a polynomial with real coefficients.

b. Addition of two polynomials is incomparably simpler for polynomials in their coefficient forms, because, in general, knowing the roots of polynomials $p(x)$ and $q(x)$ helps little in deducing the root values of their sum $p(x) + q(x)$.

c. Multiplication of two polynomials is trivial when they are represented in their factorized form. Indeed, if

$$p(x) = a'_n(x - x'_1) \cdots (x - x'_n) \quad \text{and} \quad q(x) = a''_m(x - x''_1) \cdots (x - x''_m),$$

then

$$p(x)q(x) = a'_n a''_n (x - x'_1) \cdots (x - x'_n)(x - x''_1) \cdots (x - x''_m).$$

To multiply two polynomials in their coefficient form, we need to multiply out

$$p(x)q(x) = (a'_n x^n + \cdots + a'_0)(a''_m x^m + \cdots + a''_0)$$

and collect similar terms to get the product represented in the coefficient form as well.

12. For the general case of n points, *Lagrange's interpolation formula* looks as follows:

$$p(x) = \sum_{i=1}^{n} y_i \frac{(x - x_1) \cdots (x - x_{i-1})(x - x_{i+1}) \cdots (x - x_n)}{(x_i - x_1) \cdots (x_i - x_{i-1})(x_i - x_{i+1}) \cdots (x_i - x_n)}.$$

It's easy to see that when $x = x_i$, all the addends in the sum are equal to zero except the ith one that is equal to y_i.

Exercises 6.6

1. a. Prove the equality

$$\text{lcm}(m, n) = \frac{m \cdot n}{\text{gcd}(m, n)}$$

that underlies the algorithm for computing $\text{lcm}(m, n)$.

b. Euclid's algorithm is known to be in $O(\log n)$. If it is the algorithm that is used for computing $\text{gcd}(m, n)$, what is the efficiency of the algorithm for computing $\text{lcm}(m, n)$?

2. You are given a list of numbers for which you need to construct a min-heap. (A min-heap is a complete binary tree in which every key is less than or equal to the keys in its children.) How would you use an algorithm for constructing a max-heap (a heap as defined in Section 6.4) to construct a min-heap?

3. Prove that the number of different paths of length $k > 0$ from the ith vertex to the jth vertex in a graph (undirected or directed) equals the (i, j)th element of A^k where A is the adjacency matrix of the graph.

4. a. Design an algorithm with a time efficiency better than cubic for checking whether a graph with n vertices contains a cycle of length 3 [Man89, p. 326].

b. Consider the following algorithm for the same problem. Starting at an arbitrary vertex, traverse the graph by depth-first search and check whether its depth-first search forest has a vertex with a back edge leading to its grandparent. If it does, the graph contains a triangle; if it does not, the graph does not contain a triangle as its subgraph. Is this algorithm correct?

5. Given $n > 3$ points $P_1 = (x_1, y_1), ..., P_n = (x_n, y_n)$ in the coordinate plane, design an algorithm to check whether all the points lie within a triangle with its vertices at three of the points given. (You can either design an algorithm from scratch or reduce the problem to another one with a known algorithm.)

6. Consider the problem of finding, for a given positive integer n, the pair of integers whose sum is n and whose product is as large as possible. Design an efficient algorithm for this problem and indicate its efficiency class.

7. The assignment problem introduced in Section 3.4 can be stated as follows: There are n people who need to be assigned to execute n jobs, one person per job. (That is, each person is assigned to exactly one job and each job is assigned to exactly one person.) The cost that would accrue if the ith person is assigned to the jth job is a known quantity $C[i, j]$ for each pair

$i, j = 1, ..., n$. The problem is to assign the people to the jobs to minimize the total cost of the assignment. Express the assignment problem as a 0-1 linear programming problem.

8. Solve the instance of the linear programming problem given in Section 6.6:

$$\begin{aligned} \text{maximize} \quad & 0.10x + 0.07y + 0.03z \\ \text{subject to} \quad & x + y + z = 100 \\ & x \leq \tfrac{1}{3}y \\ & z \geq 0.25(x + y) \\ & x \geq 0, \;\; y \geq 0, \;\; z \geq 0. \end{aligned}$$

9. The graph-coloring problem is usually stated as the vertex-coloring problem: Assign the smallest number of colors to vertices of a given graph so that no two adjacent vertices are the same color. Consider the ***edge-coloring*** problem: Assign the smallest number of colors possible to edges of a given graph so that no two edges with the same endpoint are the same color. Explain how the edge-coloring problem can be reduced to a vertex-coloring problem.

10. Consider the two-dimensional ***post office location problem***: given n points $(x_1, y_1), ..., (x_n, y_n)$ in the Cartesian plane, find a location (x, y) for a post office that minimizes $\frac{1}{n}\sum_{i=1}^{n}(|x_i - x| + |y_i - y|)$, the average Manhattan distance from the post office to these points. Explain how this problem can be efficiently solved by the problem reduction technique, provided the post office does not have to be located at one of the input points.

11. *Jealous husbands* There are $n \geq 2$ married couples who need to cross a river. They have a boat that can hold no more than two people at a time. To complicate matters, all the husbands are jealous and will not agree on any crossing procedure that would put a wife on the same bank of the river with another woman's husband without the wife's husband being there too, even if there are other people on the same bank. Can they cross the river under such constraints?

    a. Solve the problem for $n = 2$.

    b. Solve the problem for $n = 3$, which is the classical version of this problem.

    c. Does the problem have a solution for $n \geq 4$? If it does, indicate how many river crossings it will take; if it does not, explain why.

12. $\triangleright$ *Double-n dominoes* Dominoes are small rectangular tiles with dots called spots or pips embossed at both halves of the tiles. A standard "double-six" domino set has 28 tiles: one for each unordered pair of integers from $(0,0)$ to $(6,6)$. In general, a "double-n" domino set would consist of domino tiles for each unordered pair of integers from $(0,0)$ to (n,n). Determine all values of n for which one constructs a ring made up of all the tiles in a double-n domino set.

Hints to Exercises 6.6

1. a. Use the rules for computing $\text{lcm}(m, n)$ and $\gcd(m, n)$ from the prime factors of m and n.

   b. The answer immediately follows from the formula for computing $\text{lcm}(m, n)$.

2. Use a relationship between minimization and maximization problems.

3. Prove the assertion by induction on k.

4. a. Base your algorithm on the following observation: a graph contains a cycle of length 3 if and only if it has two adjacent vertices i and j that are also connected by a path of length 2.

   b. Do not jump to a conclusion in answering this question.

5. An easier solution is to reduce the problem to another one with a known algorithm. Since we did not discuss many geometric algorithms in the book, it should not be difficult to figure out to which one this problem needs to be reduced.

6. Express this problem as a maximization problem of a function in one variable.

7. Introduce double-indexed variables x_{ij} to indicate an assignment of the ith person to the jth job.

8. Take advantage of the specific features of this instance to reduce the problem to one with fewer variables.

9. Create a new graph.

10. Solve first the one-dimensional version of the post office location problem (Problem 3(a) in Exercises 3.3).

11. a., b. Create a state-space graph for the problem as it is done for the river-crossing puzzle in the section.

    c. Look at the state obtained after the first six river crossings in the solution to part (b).

12. The problem can be solved by reduction to a well-known problem about a graph traversal.

Solutions to Exercises 6.6

1. a. Since

$$\begin{aligned}\text{lcm}(m,n) &= \text{the product of the common prime factors of } m \text{ and } n \\ &\quad \cdot \text{ the product of the prime factors of } m \text{ that are not in } n \\ &\quad \cdot \text{ the product of the prime factors of } n \text{ that are not in } m\end{aligned}$$

and

$$\gcd(m,n) = \text{the product of the common prime factors of } m \text{ and } n,$$

the product of $\text{lcm}(m,n)$ and $\gcd(m,n)$ is equal to

$$\begin{aligned}&\text{the product of the common prime factors of } m \text{ and } n \\ &\cdot \text{ the product of the prime factors of } m \text{ that are not in } n \\ &\cdot \text{ the product of the prime factors of } n \text{ that are not in } m \\ &\cdot \text{ the product of the common prime factors of } m \text{ and } n.\end{aligned}$$

Since the product of the first two terms is equal to m and the product of the last two terms is equal to n, we showed that $\text{lcm}(m,n) \cdot \gcd(m,n) = m \cdot n$, and, hence,

$$\text{lcm}(m,n) = \frac{m \cdot n}{\gcd(m,n)}.$$

b. If $\gcd(m,n)$ is computed in $O(\log n)$ time, $\text{lcm}(m,n)$ will also be computed in $O(\log n)$ time, because one extra multiplication and one extra division take only constant time.

2. Replace every key K_i of a given list by $-K_i$ and apply a max-heap construction algorithm to the new list. Then change the signs of all the keys again.

3. The induction basis: For $k = 1$, $A^1[i,j]$ is equal to 1 or 0 depending on whether there is an edge from vertex i to vertex j. In either case, it is also equal to the number of paths of length 1 from i to j. For the general step, assume that for a positive integer k, $A^k[i,j]$ is equal to the number of different paths of length k from vertex i to vertex j. Since $A^{k+1} = A^k A$, we have the following equality for the (i,j) element of A^{k+1}:

$$A^{k+1}[i,j] = A^k[i,1]A[1,j] + \cdots + A^k[i,t]A[t,j] + \cdots + A^k[i,n]A[n,j],$$

where $A^k[i,t]$ is equal to the number of different paths of length k from vertex i to vertex t according to the induction hypothesis and $A[t,j]$ is equal to 1 or 0 depending on whether there is an edge from vertex t to

vertex j for $t = 1, ..., n$. Further, any path of length $k+1$ from vertex i to vertex j must be made up of a path of length k from vertex i to some intermediate vertex t and an edge from that t to vertex j. Since for different intermediate vertices t we get different paths, the formula above yields the total number of different paths of length $k+1$ from i to j.

4. a. For the adjacency matrix A of a given graph, compute A^2 with an algorithm whose time efficiency is better than cubic (e.g., Strassen's matrix multiplication discussed in Section 5.4). Check whether there exists a nonzero element $A[i, j]$ in the adjacency matrix such that $A^2[i, j] > 0$: if there is, the graph contains a triangle subgraph, if there is not, the graph does not contain a triangle subgraph.

   b.

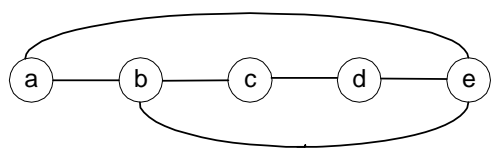

The algorithm is incorrect because the condition is sufficient but not necessary for a graph to contain a cycle of length 3. Consider, as a counterexample, the DFS tree of the traversal that starts at vertex a of the following graph and resolves ties according to alphabetical order of vertices:

   It does not contain a back edge to a grandparent of a vertex, but the graph does have a cycle of length 3: $a - b - e - a$.

5. The problem can be reduced to the question about the convex hull of a given set of points: if the convex hull is a triangle, the answer is yes, otherwise, the answer is no. There are several algorithms for finding the convex hull for a set of points; quickhull, which was discussed in Section 5.5, is particularly appropriate for this application.

6. Let x be one of the numbers in question; hence, the other number is $n - x$. The problem can be posed as the problem of maximizing $f(x) = x(n - x)$ on the set of all integer values of x. Since the graph of $f(x) = x(n - x)$ is a parabola with the apex at $x = n/2$, the solution is $n/2$ if n is even and $\lfloor n/2 \rfloor$ (or $\lceil n/2 \rceil$) if n is odd. Hence, the numbers in question can be computed as $\lfloor n/2 \rfloor$ and $n - \lfloor n/2 \rfloor$, which works both for even and odd values of n. Assuming that one division by 2 takes a constant time irrespective of n's size, the algorithm's time efficiency is clearly in $\Theta(1)$.

7. Let x_{ij} be a 0-1 variable indicating an assignment of the ith person to the jth job (or, in terms of the cost matrix C, a selection of the matrix element from the ith row and the jth column). The assignment problem can then be posed as the following 0–1 linear programming problem:

$$\begin{array}{ll} \text{minimize} & \sum_{i=1}^{n}\sum_{j=1}^{n} c_{ij}x_{ij} \qquad \text{(the total assignment cost)} \\ \text{subject to} & \sum_{j=1}^{n} x_{ij} = 1 \text{ for } i = 1, ...n \text{ (person } i \text{ is assigned to one job)} \\ & \sum_{i=1}^{n} x_{ij} = 1 \text{ for } j = 1, ...n \text{ (job } j \text{ is assigned to one person)} \\ & x_{ij} \in \{0, 1\} \quad \text{for } i = 1, ..., n \text{ and } j = 1, ..., n \end{array}$$

8. We can exploit the specific features of the instance in question to solve it by the following reasoning. Since the expected return from cash is the smallest, the value of cash investment needs to be minimized. Hence, $z = 0.25(x + y)$ in an optimal solution. Substituting $z = 0.25(x + y)$ into $x + y + z = 100$, yields $x + y = 80$ and hence $z = 20$. Similarly, since the expected return on stocks is larger than that of bonds, the amount invested in stocks needs to be maximized. Hence, in an optimal allocation $x = y/3$. Substituting this into $x+y = 80$ yields $y = 60$ and $x = 20$. Thus, the optimal allocation is to put 20 million in stocks, 60 millions in bonds, and 20 million in cash.

   Note: This method should not be construed as having a power beyond this particular instance. Generally speaking, we need to use general algorithms such as the simplex method for solving linear programming problems with three or more unknowns. A special technique applicable to instances with only two variables is discussed in Section 10.1 (see also the solution to Problem 12 in Exercises 3.3).

9. Create a new graph whose vertices represent the edges of the given graph and connect two vertices in the new graph by an edge if and only if these vertices represent two edges with a common endpoint in the original graph. A solution of the vertex-coloring problem for the new graph solves the edge-coloring problem for the original graph.

10. The problem is obviously equivalent to minimizing independently $\frac{1}{n}\sum_{i=1}^{n} |x_i - x|$ and $\frac{1}{n}\sum_{i=1}^{n} |y_i - y|$. Thus we have two instances of the same problem, whose solution is the median of the numbers defining the instance (see the solution to Problem 2a in Exercises 3.3). Thus, x and y can be found by computing the medians of $x_1, x_2, ..., x_n$ and $y_1, y_2, ..., y_n$, respectively.

11. a.

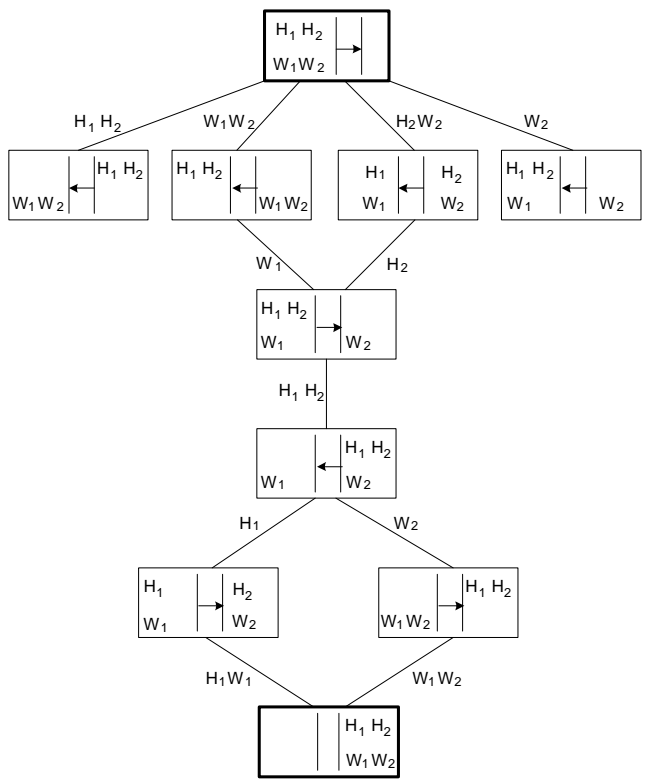

Here is a state-space graph for the two jealous husbands puzzle: H_i, W_i denote the husband and wife of couple i ($i = 1, 2$), respectively; the two bars | | denote the river; the arrow indicates the direction of the next trip, which is defined by the boat's location. (For the sake of simplicity, the

graph doesn't include crossings that differ by obvious index substitutions such as starting with the first couple H_1W_1 crossing the river instead of the second one H_2W_2.) The vertices corresponding to the initial and final states are shown in bold.

There are four simple paths from the initial-state vertex to the final-state vertex, each five edges long, in this graph. If specified by their edges, they are:

$$\begin{array}{lllll} W_1W_2 & W_1 & H_1H_2 & H_1 & H_1W_1 \\ W_1W_2 & W_1 & H_1H_2 & W_2 & W_1W_2 \\ H_2W_2 & H_2 & H_1H_2 & H_1 & H_1W_1 \\ H_2W_2 & H_2 & H_1H_2 & W_2 & W_1W_2 \end{array}$$

Hence, there are four (to within obvious symmetric substitutions) optimal solutions to this problem, each requiring five river crossings.

b.

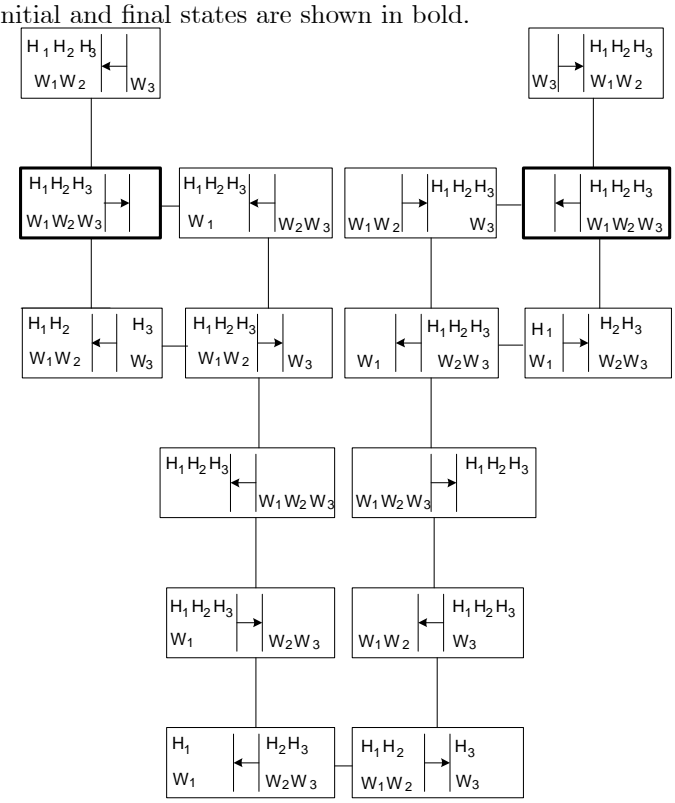

Here is a state-space graph for the three jealous husbands puzzle: H_i, W_i denote the husband and wife of couple i ($i = 1, 2, 3$), respectively; the two bars | | denote the river; the arrow indicates the possible direction

of the next trip, which is defined by the boat's location. (For the sake of simplicity, the graph doesn't include crossings that differ by obvious index substitutions such as starting with the first or second couple crossing the river instead of the third one H_3W_3.) The vertices corresponding to the initial and final states are shown in bold.

There are four simple paths from the initial-state vertex to the final-state vertex, each eleven edges long, in this graph. If specified by their edges, they are:

W_2W_3	W_2	W_1W_2	W_1	H_2H_3	H_2W_2	H_1H_2	W_3	W_2W_3	W_2	W_1W_2
W_2W_3	W_2	W_1W_2	W_1	H_2H_3	H_2W_2	H_1H_2	W_3	W_2W_3	H_1	H_1W_1
H_3W_3	H_3	W_1W_2	W_1	H_2H_3	H_2W_2	H_1H_2	W_3	W_2W_3	W_2	W_1W_2
H_3W_3	H_3	W_1W_2	W_1	H_2H_3	H_2W_2	H_1H_2	W_3	W_2W_3	H_1	H_1W_1

Hence, there are four (to within obvious symmetric substitutions) optimal solutions to this problem, each requiring eleven river crossings.

c. The problem doesn't have a solution for the number of couples $n \geq 4$. If we start with one or more extra (i.e., beyond 3) couples, no new qualitatively different states will result and after the first six river crossings (see the solution to part (b)), we will arrive at the state with $n-1$ couples

and the boat on the original bank and one couple on the other bank. The only allowed transition from that state will be going back to its predecessor by ferrying a married couple to the other side.

12. One can reduce the problem to the question about existence of an Eulerian circuit in a complete graph with $n+1$ vertices. Vertex i, $0 \leq i \leq n$, in this graph represents a possible number of spots on one of the two halves of an n-domino, and an edge between vertices i and j represents the domino with i and j spots on its halves. The doubles can be either eliminated until a ring including all the other dominoes is constructed and then inserted between any two dominoes with the same number of spots, or they can be represented by loops (edges connecting vertices to themselves). Obviously, an Eulerian circuit in such a graph would specify a ring of all n-dominoes and vice versa. By a well-known theorem—see also Problem 4 in Exercises 1.3—a connected graph has an Eulerian circuit if and only if all its vertices have even degrees. It is the case for the graph in question if and only if n is even. An algorithm for constructing an Eulerian circuit is the subject of Problem 9 in Exercises 4.5.

This file contains the exercises, hints, and solutions for Chapter 7 of the book "Introduction to the Design and Analysis of Algorithms," 3rd edition, by A. Levitin. The problems that might be challenging for at least some students are marked by $\triangleright$; those that might be difficult for a majority of students are marked by $\blacktriangleright$.

Exercises 7.1

1. Is it possible to exchange numeric values of two variables, say, u and v, without using any extra storage?

2. Will the comparison-counting algorithm work correctly for arrays with equal values?

3. Assuming that the set of possible list values is $\{a,\ b,\ c,\ d\}$, sort the following list in alphabetical order by the distribution-counting algorithm:

$$b,\quad c,\quad d,\quad c,\quad b,\quad a,\quad a,\quad b.$$

4. Is the distribution-counting algorithm stable?

5. Design a one-line algorithm for sorting any array of size n whose values are n distinct integers from 1 to n.

6. The ***ancestry problem*** asks to determine whether a vertex u is an ancestor of vertex v in a given binary (or, more generally, rooted ordered) tree of n vertices. Design a $O(n)$ input enhancement algorithm that provides sufficient information to solve this problem for any pair of the tree's vertices in constant time.

7. $\triangleright$ The following technique, known as ***virtual initialization***, provides a time-efficient way to initialize just some elements of a given array $A[0..n-1]$ so that for each of its elements, we can say in constant time whether it has been initialized and, if it has been, with which value. This is done by utilizing a variable *counter* for the number of initialized elements in A and two auxiliary arrays of the same size, say $B[0..n-1]$ and $C[0..n-1]$, defined as follows. $B[0], ..., B[counter-1]$ contain the indices of the elements of A that were initialized: $B[0]$ contains the index of the element initialized first, $B[1]$ contains the index of the element initialized second, etc. Furthermore, if $A[i]$ was the kth element ($0 \le k \le counter-1$) to be initialized, $C[i]$ contains k.

   a. Sketch the state of arrays $A[0..7]$, $B[0..7]$, and $C[0..7]$ after the three assignments

$$A[3] \leftarrow x;\quad A[7] \leftarrow z;\quad A[1] \leftarrow y.$$

   b. In general, how can we check with this scheme whether $A[i]$ has been initialized and, if it has been, with which value?

8. *Least distance sorting* There are ten Egyptian stone statutes standing in a row in an art gallery hall. A new currator wants to move them so that the statues are ordered by their height. How should this be done to minimize the total distance that the statues are moved.

9. a. Write a program for multiplying two sparse matrices, a $p \times q$ matrix A and a $q \times r$ matrix B.

   b. Write a program for multiplying two sparse polynomials $p(x)$ and $q(x)$ of degrees m and n, respectively.

10. Is it a good idea to write a program that plays the classic game of tic-tac-toe with the human user by storing all possible positions on the game's 3×3 board along with the best move for each of them?

Hints to Exercises 7.1

1. Yes, it is possible. How?
2. Check the algorithm's pseudocode to see what it does upon encountering equal values.
3. Trace the algorithm on the input given (see Figure 7.2 for an example).
4. Check whether the algorithm can reverse a relative ordering of equal elements.
5. Where will $A[i]$ be in the sorted array?
6. Take advantage of the standard traversals of such trees.
7. a. Follow the definitions of the arrays B and C in the description of the method.

   b. Find, say, $B[C[3]]$ for the example in part (a).
8. Start by finding the target positions for all the statures.
9. a. Use linked lists to hold nonzero elements of the matrices.

   b. Represent each of the given polynomials by a linked list with nodes containing exponent i and coefficient a_i for each nonzero term $a_i x^i$.
10. You may use a search of the literature/Internet to answer this question.

Solutions to Exercises 7.1

1. The following operations will exchange values of variables u and v:
   $u \leftarrow u + v$ $\quad //u$ holds $u + v$, v holds v
   $v \leftarrow u - v$ $\quad //u$ holds $u + v$, v holds u
   $u \leftarrow u - v$ $\quad //u$ holds v, v holds u

   Note: The same trick is applicable, in fact, to any binary data by employing the "exclusive or" (XOR) operation:
   $u \leftarrow u\text{XOR}v$
   $v \leftarrow u\text{XOR}v$
   $u \leftarrow u\text{XOR}v$

2. Yes, it will work correctly for arrays with equal elements.

3. Input: A: $b,\ c,\ d,\ c,\ b,\ a,\ a,\ b$

   Frequencies

a	b	c	d
2	3	2	1

   Distribution values

a	b	c	d
2	5	7	8

	$D[a..d]$				$S[0..7]$							
$A[7] = b$	2	**5**	7	8					b			
$A[6] = a$	**2**	4	7	8		a						
$A[5] = a$	**1**	4	7	8	a							
$A[4] = b$	0	**4**	7	8				b				
$A[3] = c$	0	3	**7**	8							c	
$A[2] = d$	0	3	6	**8**								d
$A[1] = c$	0	3	**6**	7						c		
$A[0] = b$	0	**3**	5	7			b					

4. Yes, it is stable because the algorithm scans its input right-to-left and puts equal elements into their section of the sorted array right-to-left as well.

5. **for** $i \leftarrow 0$ **to** $n - 1$ **do** $S[A[i] - 1] \leftarrow A[i]$

6. Vertex u is an ancestor of vertex v in a rooted ordered tree T if and only if the following two inequalities hold

$$preorder(u) \leq preorder(v) \quad \text{and} \quad postorder(u) \geq postorder(v),$$

   where *preorder* and *postorder* are the numbers assigned to the vertices by the preorder and postorder traversals of T, respectively. Indeed, preorder traversal visits recursively the root and then the subtrees numbered from left to right. Therefore,

$$preorder(u) \leq preorder(v)$$

if and only if either u is an ancestor of v (i.e., u is on the simple path from the root's tree to v) or u is to the left of v (i.e., u and v are not on the same simple path from the root to a leaf and $T(u)$ is to the left of $T(v)$ where $T(u)$ and $T(v)$ are the subtrees of the nearest common ancestor of u and v, respectively). Similarly, postorder traversal visits recursively the subtrees numbered from left to right and then the root. Therefore,

$$postorder(u) \geq postorder(v)$$

if and only if either u is an ancestor of v or v is to the left of u. Hence,

$$preorder(u) \leq preorder(v) \quad \text{and} \quad postorder(u) \geq postorder(v)$$

is necessary and sufficient for u to be an ancestor of v.

The time efficiencies of both traversals are in $O(n)$ (Section 5.3); once the preorder and postorder numbers are precomputed, checking the two inequalities takes constant time for any given pair of the vertices.

7. a.

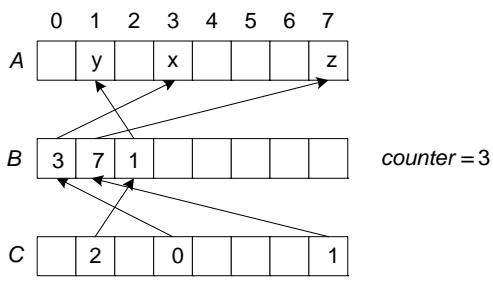

The following diagram depicts the results of these assignments (the values of the unspecified elements in the arrays are undefined):

b. $A[i]$ is initialized if and only if $0 \leq C[i] \leq counter - 1$ and $B[C[i]] = i$. (It is useful to note that the elements of array C define the inverse to the mapping defined by the elements of array B.) Hence, if these two conditions hold, $A[i]$ contains the value it has been initialized with; otherwise, it has not been initialized.

8. Count for each statue the total number of statues shorter than it, as it is done by comparison counting sort. Then use these counts to move the statues from their current positions $i = 0, 1, ..., 9$ to their target positions $Count[0]$, $Count[1]$,...,$Count[9]$. For example, this can be done as follows. Take the first statue that is not in its target position, i.e., $i \neq Count[i]$, and move it to its target position $Count[i]$, move the statue from the current position $Count[i]$ to that statue's target position $Count[Count[i]]$, and so on. If there remains a statue still not in its target position, repeat this step

starting with the next such stature. Since every statue is moved directly to its final position, the algorithm obviously minimizes the total distance that the statues are moved. Note that the target positions can also be found by sorting on paper pairs (statue id, statue height) in increasing order of heights by any sorting algorithm, where statue id can be any statue identifier such as its initial position or inventory number or some name.

9. n/a

10. Taking into account the board's symmetries, there are 765 essentially different positions in this game..It is easier to use the minimax algorithm with the standard position evaluation function defined as the difference between the number of lines still open for the computer win and that for the opponent win.

Exercises 7.2

1. Apply Horspool's algorithm to search for the pattern `BAOBAB` in the text

   `BESS_KNEW_ABOUT_BAOBABS`

2. Consider the problem of searching for genes in DNA sequences using Horspool's algorithm. A DNA sequence consists of a text on the alphabet {`A`, `C`, `G`, `T`} and the gene or gene segment is the pattern.

   a. Construct the shift table for the following gene segment of your chromosome 10:

   `TCCTATTCTT`

   b. Apply Horspool's algorithm to locate the above pattern in the following DNA sequence:

   `TTATAGATCTCGTATTCTTTTATAGATCTCCTATTCTT`

3. How many character comparisons will be made by Horspool's algorithm in searching for each of the following patterns in the binary text of 1000 zeros?

   a. 00001

   b. 10000

   c. 01010

4. For searching in a text of length n for a pattern of length m ($n \geq m$) with Horspool's algorithm, give an example of

   a. worst-case input.

   b. best-case input.

5. Is it possible for Horspool's algorithm to make more character comparisons than the brute-force algorithm would make in searching for the same pattern in the same text?

6. If Horspool's algorithm discovers a matching substring, how large a shift should it make to search for a next possible match?

7. How many character comparisons will the Boyer-Moore algorithm make in searching for each of the following patterns in the binary text of 1000 zeros?

a. 00001

b. 10000

c. 01010

8. a. Would the Boyer-Moore algorithm work correctly with just the bad-symbol table to guide pattern shifts?

   b. Would the Boyer-Moore algorithm work correctly with just the good-suffix table to guide pattern shifts?

9. a. If the last characters of a pattern and its counterpart in the text do match, does Horspool's algorithm have to check other characters right to left, or can it check them left to right too?

   b. Answer the same question for the Boyer-Moore algorithm.

10. Implement Horspool's algorithm, the Boyer-Moore algorithm, and the brute-force algorithm of Section 3.2 in the language of your choice and run an experiment to compare their efficiencies for matching

    a. random binary patterns in random binary texts.

    b. random natural-language patterns in natural-language texts.

11. You are given two strings S and T, each n characters long. You have to establish whether one of them is a right cyclic shift of the other. For example, `PLEA` is a right cyclic rotation of `LEAP`, and vice versa. (Formally, T is a right cyclic shift of S if T can be obtained by concatenating the $(n-i)$-character suffix of S and the i-character prefix of S for some $1 \leq i \leq n$.)

    a. Design a space-efficient algorithm for the task. Indicate the space and time efficiencies of your algorithm.

    b. Design a time-efficient algorithm for the task. Indicate the time and space efficiencies of your algorithm.

Hints to Exercises 7.2

1. Trace the algorithm in the same way it is done in the section for another instance of the string-matching problem.

2. A special alphabet notwithstanding, this application is not different than applications to natural-language strings.

3. For each pattern, fill in its shift table and then determine the number of character comparisons (both successful and unsuccessful) on each trial and the total number of trials.

4. Find an example of a binary string of length m and a binary string of length n ($n \geq m$) so that Horspool's algorithm makes

   a. the largest possible number of character comparisons before making the smallest possible shift.

   b. the smallest possible number of character comparisons.

5. It is logical to try a worst-case input for Horspool's algorithm.

6. Can the algorithm shift the pattern by more than one position without the possibility of missing another matching substring?

7. For each pattern, fill in the two shift tables and then determine the number of character comparisons (both successful and unsuccessful) on each trial and the total number of trials.

8. Check the description of the Boyer-Moore algorithm.

9. Check the descriptions of the algorithms.

10. n/a

11. a. A brute-force algorithm fits the bill here.

    b. Enhance the input before a search.

Solutions to Exercises 7.2

1. The shift table for the pattern `BAOBAB` in a text comprised of English letters, the period, and a space will be

c	A	B	C	D	. . .	O	. . .	Z	.	_
$t(c)$	1	2	6	6	6	3	6	6	6	6

The actual search will proceed as shown below:

```
B E S S _ K N E W _ A B O U T _ B A O B A B S
B A O B A B                   B A O B A B
              B A O B A B           B A O B A B
                  B A O B A B
```

2. a. For the pattern `TCCTATTCTT` and the alphabet {`A`, `C`, `G`, `T`}, the shift table looks as follows:

c	A	C	G	T
$t(c)$	5	2	10	1

b. Below the text and the pattern, we list the characters of the text that are aligned with the last `T` of the pattern, along with the corresponding number of character comparisons (both successful and unsuccessful) and the shift size:

the text: `TTATAGATCTCGTATTCTTTTATAGATCTCCTATTCTT`
the pattern: `TCCTATTCTT`

`T:` 2 comparisons, shift 1
`C:` 1 comparison, shift 2
`T:` 2 comparisons, shift 1
`A:` 1 comparison, shift 5
`T:` 8 comparisons, shift 1
`T:` 3 comparisons, shift 1
`T:` 3 comparisons, shift 1
`A:` 1 comparison, shift 5
`T:` 2 comparisons, shift 1
`C:` 1 comparison, shift 2
`C:` 1 comparison, shift 2
`T:` 2 comparisons, shift 1
`A:` 1 comparison, shift 5
`T:` 10 comparisons to stop the successful search

3. a. For the pattern `00001`, the shift table is

c	0	1
$t(c)$	1	5

The algorithm will make one unsuccessful comparison and then shift the pattern one position to the right on each of its trials:

```
0 0 0 0 0 0                                   0 0 0 0 0
0 0 0 0 1
  0 0 0 0 1
                etc.
                                              0 0 0 0 1
```

The total number of character comparisons will be $C = 1 \cdot 996 = 996$.

b. For the pattern `10000`, the shift table is

c	`0`	`1`
$t(c)$	1	4

The algorithm will make four successful and one unsuccessful comparison and then shift the pattern one position to the right on each of its trials:

```
0 0 0 0 0 0                                   0 0 0 0 0
1 0 0 0 0
  1 0 0 0 0
                etc.
                                              1 0 0 0 0
```

The total number of character comparisons will be $C = 5 \cdot 996 = 4980$.

c. For the pattern `01010`, the shift table is

c	`0`	`1`
$t(c)$	2	1

The algorithm will make one successful and one unsuccessful comparison and then shift the pattern two positions to the right on each of its trials:

```
0 0 0 0 0 0                                   0 0 0 0 0 0
0 1 0 1 0
    0 1 0 1 0
                etc.
                                              0 1 0 1 0
```

The left end of the pattern in the trials will be aligned against the text's characters in positions 0, 2, 4, ..., 994, which is 498 trials. (We can also get this number by looking at the positions of the right end of the pattern. This leads to finding the largest integer k such that $4 + 2(k - 1) \leq 999$, which is $k = 498$.) Thus, the total number of character comparisons will be $C = 2 \cdot 498 = 996$.

4. a. The worst case: e.g., searching for the pattern $\underbrace{\texttt{1}\texttt{0...0}}_{m-1}$ in the text of n 0's. $C_w = m(n-m+1)$.

   b. The best case: e.g., searching for the pattern $\underbrace{\texttt{0...0}}_{m}$ in the text of n 0's. $C_b = m$.

5. Yes: e.g., for the pattern $\underbrace{\texttt{1}\texttt{0...0}}_{m-1}$ and the text $\underbrace{\texttt{0...0}}_{n}$, $C_{bf} = n-m+1$ while $C_{Horspool} = m(n-m+1)$.

6. We can shift the pattern exactly in the same manner as we would in the case of a mismatch, i.e., by the entry $t(c)$ in the shift table for the text's character c aligned against the last character of the pattern.

7. a. For the pattern 00001, the shift tables will be filled as follows:

the bad-symbol table

c	0	1
$t_1(c)$	1	5

.

the good-suffix table

k	the pattern	d_2
1	0000**1**	5
2	000**01**	5
3	00**001**	5
4	0**0001**	5

On each of its trials, the algorithm will make one unsuccessful comparison and then shift the pattern by $d_1 = \max\{t_1(0) - 0,\ 1\} = 1$ position to the right without consulting the good-suffix table:

```
0 0 0 0 0 0                                  0 0 0 0 0
0 0 0 0 1
  0 0 0 0 1
                etc.
                                             0 0 0 0 1
```

The total number of character comparisons will be $C = 1 \cdot 996 = 996$.

   b. For the pattern 10000, the shift tables will be filled as follows:

the bad-symbol table

c.	0	1
$t_1(c)$	1	4

.

the good-suffix table

k	the pattern	d_2
1	1000**0**	3
2	100**00**	2
3	10**000**	1
4	**10000**	5

.

On each of its trials, the algorithm will make four successful and one

unsuccessful comparison and then shift the pattern by the maximum of $d_1 = \max\{t_1(0) - 4,\ 1\} = 1$ and $d_2 = t_2(4) = 5$, i.e., by 5 characters to the right:

```
0 0 0 0 0 0 0 0 0 0                     0 0 0 0 0
1 0 0 0 0
            1 0 0 0 0
                              etc.
                                        1 0 0 0 0
```

The total number of character comparisons will be $C = 5 \cdot 200 = 1000$.

c. For the pattern `01010`, the shift tables will be filled as follows:

the bad-symbol table

c	0	1
$t_1(c)$	2	1

.

the good-suffix table

k	the pattern	d_2
1	0101**0**	4
2	010**10**	4
3	01**010**	2
4	0**1010**	2

.

On each trial, the algorithm will make one successful and one unsuccessful comparison. The shift's size will be computed as the maximum of $d_1 = \max\{t_1(0) - 1,\ 1\} = 1$ and $d_2 = t_2(1) = 4$, which is 4. If we count character positions starting with 0, the right end of the pattern in the trials will be aligned against the text's characters in positions 4, 8, 12, ..., with the last term in this arithmetic progression less than or equal to 999. This leads to finding the largest integer k such that $4 + 4(k - 1) \leq 999$, which is $k = 249$.

```
0 0 0 0 0 0                             0 0 0 0 0 0
0 1 0 1 0
          0 1 0 1 0
                              etc.
                                      0 1 0 1 0
```

Thus, the total number of character comparisons will be $C = 2 \cdot 249 = 498$.

8. a. Yes, the Boyer-Moore algorithm can get by with just the bad-symbol shift table.

   b. No: The bad-symbol table is necessary because it's the only one used by the algorithm if the first pair of characters does not match.

9. a. Horspool's algorithm can also compare the remaining $m - 1$ characters of the pattern from left to right because it shifts the pattern based only on the text's character aligned with the last character of the pattern.

b. The Boyer-Moore algorithm must compare the remaining $m-1$ characters of the pattern from right to left because of the good-suffix shift table.

10. n/a

11. a. The following brute-force algorithm is based on straightforward checking of the circular shift definition.

Algorithm *RightCyclicShift*($S[0..n-1]$, $T[0..n-1]$)
//Checks by brute force whether string T is a right cyclic shift of string S
//Input: Strings $S[0..n-1]$ and $T[0..n-1]$
//Output: Returns **true** if T is a right cyclic shift of S and **false** otherwise
for $i \leftarrow 0$ **to** $n-1$ **do** //try cyclic shift i positions to the right
  $k \leftarrow 0$ //number of matched characters
  while $k \leq n-1$ **and** $S[(i+k) \bmod n] = T[k]$ **do**
    $k \leftarrow k+1$
  if $k = n$ **return true**
return false

The algorithm uses no extra space, and its time efficiency is clearly $O(n^2)$. (It's $\Theta(n^2)$ in the worst case.)

b. A more time-efficient algorithm is to append the $(n-1)$-character prefix of S to the end of S and then search for T in this expanded string by the Boyer-Moore algorithm. The time efficiencies of appending the prefix and searching for the pattern of length n in the text of length $2n-1$ add to $\Theta(n)+O(n)=\Theta(n)$. The extra space used is $\Theta(n)$ for the appended prefix and $\Theta(|\Sigma|)+\Theta(n)$ for the two shift tables, where $|\Sigma|$ is the character alphabet size. Hence the space efficiency of the algorithm is $\Theta(n)+\Theta(|\Sigma|)$.

Exercises 7.3

1. For the input 30, 20, 56, 75, 31, 19 and hash function $h(K) = K \bmod 11$

   a. construct the open hash table.

   b. find the largest number of key comparisons in a successful search in this table.

   c. find the average number of key comparisons in a successful search in this table.

2. For the input 30, 20, 56, 75, 31, 19 and hash function $h(K) = K \bmod 11$

   a. construct the closed hash table.

   b. find the largest number of key comparisons in a successful search in this table.

   c. find the average number of key comparisons in a successful search in this table.

3. Why is it not a good idea for a hash function to depend on just one letter (say, the first one) of a natural-language word?

4. Find the probability of all n keys being hashed to the same cell of a hash table of size m if the hash function distributes keys evenly among all the cells of the table.

5. ►The ***birthday paradox*** asks how many people should be in a room so that the chances are better than even that two of them will have the same birthday (month and day). Find the quite unexpected answer to this problem. What implication for hashing does this result have?

6. Answer the following questions for the separate-chaining version of hashing.

   a. Where would you insert keys if you knew that all the keys in the dictionary are distinct? Which dictionary operations, if any, would benefit from this modification?

   b. We could keep keys of the same linked list sorted. Which of the dictionary operations would benefit from this modification? How could we take advantage of this if all the keys stored in the entire table need to be sorted?

7. Explain how to use hashing to check whether all elements of a list are distinct. What is the time efficiency of this application? Compare its

efficiency with that of the brute-force algorithm (Section 2.3) and of the presorting-based algorithm (Section 6.1).

8. Fill in the following table with the average-case (as the first entry) and worst-case (as the second entry) efficiency classes for the five implementations of the ADT dictionary:

	unordered array	ordered array	binary search tree	balanced search tree	hashing
search					
insertion					
deletion					

9. We have discussed hashing in the context of techniques based on space–time trade-offs. But it also takes advantage of another general strategy. Which one?

10. Write a computer program that uses hashing for the following problem. Given a natural-language text, generate a list of distinct words with the number of occurrences of each word in the text. Insert appropriate counters in the program to compare the empirical efficiency of hashing with the corresponding theoretical results.

Hints to Exercises 7.3

1. Apply the open hashing (separate chaining) scheme to the input given as it is done in the text for another input (see Figure 7.5). Then compute the largest number and average number of comparisons for successful searches in the constructed table.

2. Apply the closed hashing (open addressing) scheme to the input given as it is done in the text for another input (see Figure 7.6). Then compute the largest number and average number of comparisons for successful searches in the constructed table.

3. How many different addresses can such a hash function produce? Would it distribute keys evenly?

4. The question is quite similar to computing the probability of having the same result in n throws of a fair die.

5. Find the probability that n people have different birthdays. As to the hashing connection, what hashing phenomenon deals with coincidences?

6. a. There is no need to insert a new key at the end of the linked list it is hashed to.

   b. Which operations are faster in a sorted linked list and why? For sorting, do we have to copy all elements in the nonempty lists in an array and then apply a general purpose sorting algorithm, or is there a way to take advantage of the sorted order in each of the nonempty linked lists?

7. A direct application of hashing solves the problem.

8. Consider this question as a mini-review: the answers are in Section 7.3 for hashing and in the appropriate sections of the book for the others. Of course, you should use the best algorithms available.

9. If you need to refresh you memory, check the book's table of contents.

10. n/a

Solutions to Exercises 7.3

1. a.
   The list of keys: 30, 20, 56, 75, 31, 19
   The hash function: $h(K) = K \bmod 11$
   The hash addresses:

K	30	20	56	75	31	19
$h(K)$	8	9	1	9	9	8

   The open hash table:

0	1	2	3	4	5	6	7	8	9	10
	↓ 56							↓ 30 ↓ 19	↓ 20 ↓ 75 ↓ 31	

   b. The largest number of key comparisons in a successful search in this table is 3 (in searching for $K = 31$).

   c. The average number of key comparisons in a successful search in this table, assuming that a search for each of the six keys is equally likely, is

$$\frac{1}{6} \cdot 1 + \frac{1}{6} \cdot 1 + \frac{1}{6} \cdot 1 + \frac{1}{6} \cdot 2 + \frac{1}{6} \cdot 3 + \frac{1}{6} \cdot 2 = \frac{10}{6} \approx 1.7.$$

2. a.
   The list of keys: 30, 20, 56, 75, 31, 19
   The hash function: $h(K) = K \bmod 11$
   The hash addresses:

K	30	20	56	75	31	19
$h(K)$	8	9	1	9	9	8

0	1	2	3	4	5	6	7	8	9	10
								30		
								30	20	
	56							30	20	
	56							30	20	75
31	56							30	20	75
31	56	19						30	20	75

   b. The largest number of key comparisons in a successful search is 6 (when searching for $K = 19$).

   c. The average number of key comparisons in a successful search in this table, assuming that a search for each of the six keys is equally likely, is

$$\frac{1}{6} \cdot 1 + \frac{1}{6} \cdot 1 + \frac{1}{6} \cdot 1 + \frac{1}{6} \cdot 2 + \frac{1}{6} \cdot 3 + \frac{1}{6} \cdot 6 = \frac{14}{6} \approx 2.3.$$

3. The number of different values of such a function would be obviously limited by the size of the alphabet. Besides, it is usually not the case that the probability of a word to start with a particular letter is the same for all the letters.

4. The probability of all n keys to be hashed to a particular address is equal to $\left(\frac{1}{m}\right)^n$. Since there are m different addresses, the answer is $\left(\frac{1}{m}\right)^n m = \frac{1}{m^{n-1}}$.

5. The probability of n people having different birthdays is $\frac{364}{365}\frac{363}{365}\cdots\frac{365-(n-1)}{365}$. The smallest value of n for which this expression becomes less than 0.5 is 23. Sedgewick and Flajolet [SF96] give the following analytical solution to the problem:

$$(1-\frac{1}{M})(1-\frac{2}{M})\cdots(1-\frac{n-1}{M}) \approx \frac{1}{2} \quad \text{where } M = 365.$$

Taking the natural logarithms of both sides yields

$$\ln(1-\frac{1}{M})(1-\frac{2}{M})\cdots(1-\frac{n-1}{M}) \approx -\ln 2 \quad \text{or} \quad \sum_{k=1}^{n-1} \ln(1-\frac{k}{M}) \approx -\ln 2.$$

Using $\ln(1-x) \approx -x$, we obtain

$$\sum_{k=1}^{n-1} \frac{k}{M} \approx \ln 2 \quad \text{or} \quad \frac{(n-1)n}{2M} \approx \ln 2. \quad \text{Hence,} \quad n \approx \sqrt{2M \ln 2} \approx 22.5.$$

The implication for hashing is that we should expect collisions even if the size of a hash table is much larger (by more than a factor of 10) than the number of keys.

6. a. If all the keys are known to be distinct, a new key can always be inserted at the beginning of its linked list; this will make the insertion operation $\Theta(1)$. This will not change the efficiencies of search and deletion, however.

   b. Searching in a sorted list can be stopped as soon as a key larger than the search key is encountered. Both deletion (that must follow a search) and insertion will benefit for the same reason. To sort a dictionary stored in linked lists of a hash table, we can merge the k nonempty lists to get the entire dictionary sorted. (This operation is called the *k-way merge*.) To do this efficiently, it's convenient to arrange the current first elements of the lists in a min-heap.

7. Insert successive elements of the list in a hash table until a matching element is encountered or the list is exhausted. The worst-case efficiency will be in $\Theta(n^2)$: all n distinct keys are hashed to the same address so that the number of key comparisons will be $\sum_{i=1}^{n}(i-1) \in \Theta(n^2)$. The average-case efficiency, with keys distributed about evenly so that searching for each of them takes $\Theta(1)$ time, will be in $\Theta(n)$.

8. In each cell of the table, the first and second entries are the average-case and worst-case efficiencies, respectively.

	unordered array	ordered array	binary search tree	balanced search tree	hashing
search	$\Theta(n)$ $\Theta(n)$	$\Theta(\log n)$ $\Theta(\log n)$	$\Theta(\log n)$ $\Theta(n)$	$\Theta(\log n)$ $\Theta(\log n)$	$\Theta(1)$ $\Theta(n)$
insertion	$\Theta(1)$ $\Theta(1)$	$\Theta(n)$ $\Theta(n)$	$\Theta(\log n)$ $\Theta(n)$	$\Theta(\log n)$ $\Theta(\log n)$	$\Theta(1)$ $\Theta(n)$
deletion	$\Theta(1)$ $\Theta(1)$	$\Theta(n)$ $\Theta(n)$	$\Theta(\log n)$ $\Theta(n)$	$\Theta(\log n)$ $\Theta(\log n)$	$\Theta(1)$ $\Theta(n)$

9. Representation change—one of the three varieties of transform-and-conquer.

10. n/a

Exercises 7.4

1. Give examples of using an index in real-life applications that do not involve computers.

2. a. Prove the equality

$$1 + \sum_{i=1}^{h-1} 2\lceil m/2 \rceil^{i-1}(\lceil m/2 \rceil - 1) + 2\lceil m/2 \rceil^{h-1} = 4\lceil m/2 \rceil^{h-1} - 1$$

   that was used in the derivation of upper bound (7.7) for the height of a B-tree.

   b. Complete the derivation of inequality (7.7).

3. Find the minimum order of the B-tree that guarantees that the number of disk accesses in searching in a file of 100 million records does not exceed 3. Assume that the root's page is stored in main memory.

4. Draw the B-tree obtained after inserting 30 and then 31 in the B-tree in Figure 7.8. Assume that a leaf cannot contain more than three items.

5. Outline an algorithm for finding the largest key in a B-tree.

6. a. A ***top-down 2-3-4 tree*** is a B-tree of order 4 with the following modification of the *insert* operation. Whenever a search for a leaf for a new key encounters a full node (i.e., a node with three keys), the node is split into two nodes by sending its middle key to the node's parent (or, if the full node happens to be the root, the new root for the middle key is created). Construct a top-down 2-3-4 tree by inserting the following list of keys in the initially empty tree:

$$10,\ 6,\ 15,\ 31,\ 20,\ 27,\ 50,\ 44,\ 18.$$

   b. What is the principal advantage of this insertion procedure compared with the one described for 2-3 trees in Section 6.3? What is its disadvantage?

7. a. ▷ Write a program implementing a key insertion algorithm in a B-tree.

   b. ▶ Write a program for visualization of a key insertion algorithm in a B-tree.

Hints to Exercises 7.4

1. Thinking about searching for information should lead to a variety of examples.

2. a. Use the standard rules of sum manipulation and, in particular, the geometric series formula.

   b. You will need to take the logarithms base $\lceil m/2 \rceil$ in your derivation.

3. Find this value from the inequality in the text that provides the upper-bound of the B-tree's height.

4. Follow the insertion algorithm outlined in the section.

5. The algorithm is suggested by the definition of the B-tree.

6. a. Just follow the description of the algorithm given in the statement of the problem. Note that a new key is always inserted in a leaf and that full nodes are always split on the way down, even though the leaf for the new key may have a room for it.

   b. Can a split of a full node cause a cascade of splits through the chain of its ancestors? Can we get a taller search tree than necessary?

7. n/a

Solutions to Exercises 7.4

1. Here are a few common examples of using an index: labeling drawers of a file cabinet with, say, a range of letters; an index of a book's terms indicating the page or pages on which the term is defined or mentioned; marking a range of pages in an address book, a dictionary; or an encyclopedia; marking a page of a telephone book or a dictionary with the first and last entry on the page; indexing areas of a geographic map by dividing the map into square regions.

2. a.

$$\begin{aligned}
& 1+\sum_{i=1}^{h-1} 2\lceil m/2\rceil^{i-1}(\lceil m/2\rceil-1)+2\lceil m/2\rceil^{h-1} \\
= \quad & 1+2(\lceil m/2\rceil-1)\sum_{i=1}^{h-1}\lceil m/2\rceil^{i-1}+2\lceil m/2\rceil^{h-1} \\
= \quad & 1+2(\lceil m/2\rceil-1)\sum_{j=0}^{h-2}\lceil m/2\rceil^{j}+2\lceil m/2\rceil^{h-1} \\
= \quad & 1+2(\lceil m/2\rceil-1)\frac{\lceil m/2\rceil^{h-1}-1}{(\lceil m/2\rceil-1)}+2\lceil m/2\rceil^{h-1} \\
= \quad & 1+2\lceil m/2\rceil^{h-1}-2+2\lceil m/2\rceil^{h-1} \\
= \quad & 4\lceil m/2\rceil^{h-1}-1.
\end{aligned}$$

b. The inequality

$$n \geq 4\lceil m/2\rceil^{h-1}-1$$

is equivalent to

$$\frac{n+1}{4} \geq \lceil m/2\rceil^{h-1}.$$

Taking the logarithms base $\lceil m/2\rceil$ of both hand sides yields

$$\log_{\lceil m/2\rceil}\frac{n+1}{4} \geq \log_{\lceil m/2\rceil}\lceil m/2\rceil^{h-1}$$

or

$$\log_{\lceil m/2\rceil}\frac{n+1}{4} \geq h-1.$$

Hence,

$$h \leq \log_{\lceil m/2\rceil}\frac{n+1}{4}+1$$

or, since h is an integer,

$$h \leq \lfloor \log_{\lceil m/2\rceil}\frac{n+1}{4}\rfloor+1.$$

3. If the tree's root is stored in main memory, the number of disk accesses will be equal to the number of the levels minus 1, which is exactly the height of the tree. So, we need to find the smallest value of the order m so that the height of the B-tree with $n = 10^8$ keys does not exceed 3. Using the upper bound of the B-tree's height, we obtain the following inequality

$$\lfloor \log_{\lceil m/2 \rceil} \frac{n+1}{4} \rfloor + 1 \leq 3 \quad \text{or} \quad \lfloor \log_{\lceil m/2 \rceil} \frac{n+1}{4} \rfloor \leq 2.$$

By "trial and error," we can find that the smallest value of m that satisfies this inequality is 585.

4.

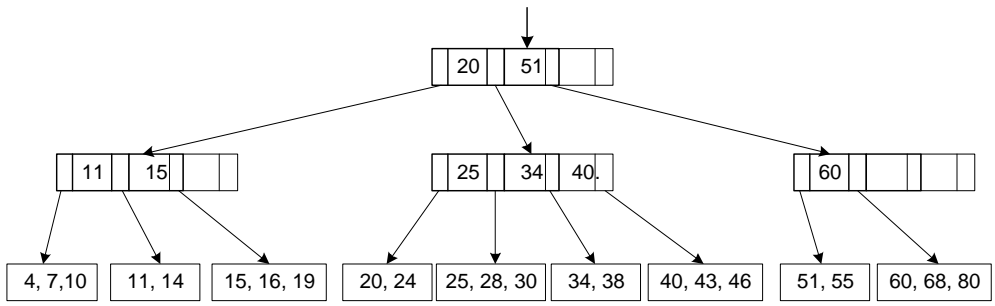

Since there is enough room for 30 in the leaf for it, the resulting B-tree will look as follows

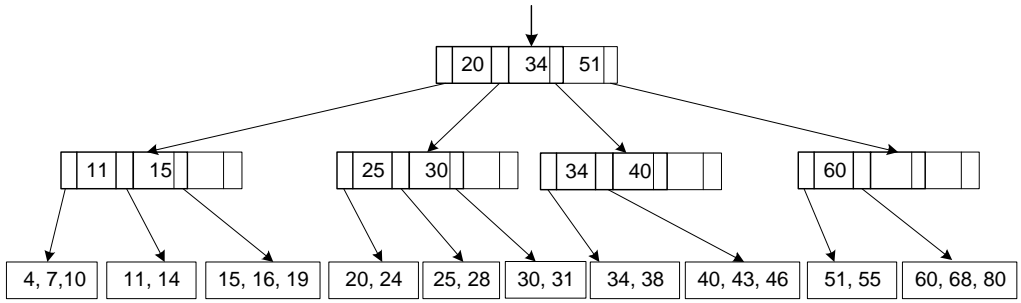

Inserting 31 will require the leaf's split and then its parent's split:

5. Starting at the root, follow the chain of the rightmost pointers to the (rightmost) leaf. The largest key is the last key in that leaf.

6. a.

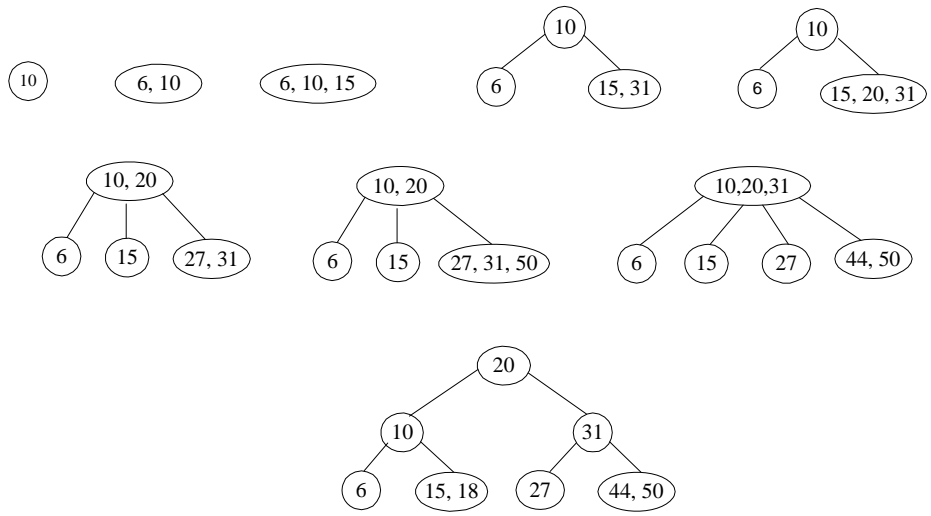

Constructing a top-down 2-3-4 tree by inserting the following list of keys in the initially empty tree:

$$10, \ 6, \ 15, \ 31, \ 20, \ 27, \ 50, \ 44, \ 18.$$

b. The principal advantage of splitting full nodes (4-nodes with 3 keys) on a way down during insertion of a new key lies in the fact that if the appropriate leaf turns out to be full, its split will never cause a chain reaction of splits because the leaf's parent will always have a room for an extra key. (If the parent is full before the insertion, it is split before the leaf is reached.) This is not the case for the insertion algorithm employed for 2-3 trees (see Section 6.3).

The disadvantage of splitting full nodes on the way down lies in the fact that it can lead to a taller tree than necessary. For the list of part (a), for example, the tree before the last one had a room for key 18 in the leaf containing key 15 and therefore didn't require a split executed by the top-down insertion.

7. n/a

This file contains the exercises, hints, and solutions for Chapter 8 of the book "Introduction to the Design and Analysis of Algorithms," 3rd edition, by A. Levitin. The problems that might be challenging for at least some students are marked by ▷; those that might be difficult for a majority of students are marked by ▶ .

Exercises 8.1

1. What does dynamic programming have in common with divide-and-conquer? What is a principal difference between them?

2. Solve the instance 5, 1, 2, 10, 6 of the coin-row problem.

3. a. Show that the time efficiency of solving the coin-row problem by straightforward application of recurrence (8.3) is exponential.

   b. Show that the time efficiency of solving the coin-row problem by exhaustive search is at least exponential.

4. Apply the dynamic programming algorithm to find all the solutions to the change-making problem for the denominations 1, 3, 5 and the amount $n = 9$.

5.

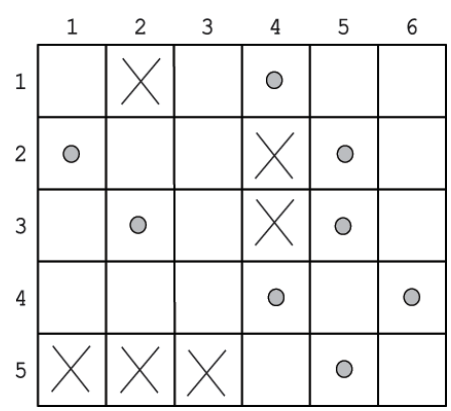

How would you modify the dynamic programming algorithm for the coin-collecting problem if some cells on the board are inaccessible for the robot? Apply your algorithm to the board below, where the inaccessible cells are shown by X's. How many optimal paths are there for this board?

6. ▷ *Rod-cutting problem* Design a dynamic programming algorithm for the following problem. Find the maximum total sale price that can be obtained by cutting a rod of n units long into integer-length pieces if the sale price of a piece i units long is p_i for $i = 1, 2, ..., n$. What are the time and space efficiencies of your algorithm?

7. *Shortest-path counting* A chess rook can move horizontally or vertically to any square in the same row or in the same column of a chessboard. Find the number of shortest paths by which a rook can move from one corner of a chessboard to the diagonally opposite corner. The length of a path is measured by the number of squares it passes through, including the first and the last squares. Solve the problem

   (a) by a dynamic programming algorithm.

   (b) by using elementary combinatorics.

8.

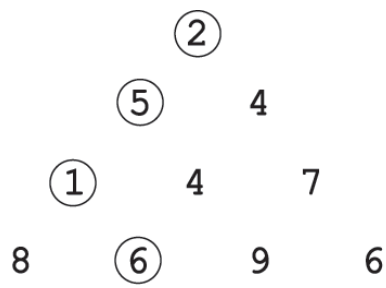

Minimum-sum descent Some positive integers are arranged in an equilateral triangle with n numbers in its base like the one shown in the figure below for $n = 4$. The problem is to find the smallest sum in a descent from the triangle apex to its base through a sequence of adjacent numbers (shown in the figure by the circles). Design a dynamic programming algorithm for this problem and indicate its time efficiency.

9. *Binomial coefficient* Design an efficient algorithm for computing the binomial coefficient $C(n, k)$ that uses no multiplications. What are the time and space efficiencies of your algorithm?

10. *Longest path in a dag* a. Design an efficient algorithm for finding the length of a longest path in a dag. (This problem is important both as a prototype of many other dynamic programming applications and in its own right because it determines the minimal time needed for completing a project comprising precedence-constrained tasks.)

    ▷ b. Show how to reduce the coin-row problem discussed in this section to the problem of finding a longest path in a dag.

11. ▶ *Maximum square submatrix* Given an $m \times n$ boolean matrix B, find its largest square submatrix whose elements are all zeros. Design a dynamic programming algorithm and indicate its time efficiency. (The algorithm may be useful for, say, finding the largest free square area on a computer screen or for selecting a construction site.)

12. ▶ *World Series odds* Consider two teams, A and B, playing a series of games until one of the teams wins n games. Assume that the probability of A winning a game is the same for each game and equal to p, and the probability of A losing a game is $q = 1 - p$. (Hence, there are no ties.) Let $P(i, j)$ be the probability of A winning the series if A needs i more games to win the series and B needs j more games to win the series.

a. Set up a recurrence relation for $P(i, j)$ that can be used by a dynamic programming algorithm.

b. Find the probability of team A winning a seven-game series if the probability of it winning a game is 0.4.

c. Write pseudocode of the dynamic programming algorithm for solving this problem and determine its time and space efficiencies.

Hints to Exercises 8.1

1. Compare the definitions of the two techniques.

2. Use the table generated by the dynamic programming algorithm in solving the problem's instance in Example 1 in the section.

3. a. The analysis is similar to that of the top-down recursive computation of the nth Fibonacci number in Section 2.5.

   b. Set up and solve a recurrence for the number of candidate solutions that need to be processed by the exhaustive search algorithm.

4. Apply the dynamic programming algorithm to the instance given as it is done in Example 2 of the section. Note that there are two optimal coin combinations here.

5. Adjust formula (8.5) for inadmissible cells and their immediate neighbors.

6. The problem is similar to the change-making problem discussed in the section.

7. a. Relate the number of the rook's shortest paths to the square in the ith row and the jth column of the chessboard to the numbers of the shortest paths to the adjacent squares.

   b. Consider one shortest path as 14 consecutive moves to adjacent squares.

8. One can solve the problem in quadratic time.

9. Use a well-known formula from elementary combinatorics relating $C(n, k)$ to smaller binomial coefficients.

10. a. Topologically sort the dag's vertices first.

    b. Create a dag with $n + 1$ vertices: one vertex to start and the others to represent the coins given.

11. Let $F(i, j)$ be the order of the largest all-zero submatrix of a given matrix with its low right corner at (i, j) Set up a recurrence relating $F(i, j)$ to $F(i - 1, j)$, $F(i, j - 1)$, and $F(i - 1, j - 1)$.

12. a. In the situation where teams A and B need i and j games, respectively, to win the series, consider the result of team A winning the game and the result of team A losing the game.

    b. Set up a table with five rows ($0 \leq i \leq 4$) and five columns ($0 \leq j \leq 4$) and fill it by using the recurrence derived in part (a).

    c. Your pseudocode should be guided by the recurrence set up in part

(a). The efficiency answers follow immediately from the table's size and the time spent on computing each of its entries.

Solutions to Exercises 8.1

1. Both techniques solve a problem by dividing it into several subproblems. But smaller subproblems in divide-and-conquer do not overlap; therefore their solutions are not stored for reuse. Smaller subproblems in dynamic programming do overlap; therefore their solutions are stored for reuse.

2. The application of the dynamic programming algorithm to the input 5, 1, 2, 10, 6, 2 in section 8.1 yielded the following table:

index	0	1	2	3	4	5	6
C		5	1	2	10	6	2
F	0	5	5	7	15	15	17

   Using the data in the first six columns, we conclude that the largest amount of money that can be obtained for the input 5, 1, 2, 10, 6 is $F(5) = 15$, which is obtained by taking coins $c_4 = 10$ and $c_1 = 5$.

3. a. The time efficiency analysis of the algorithm in question is identical to that of the top-down computation of the nth Fibonacci number in Section 2.5: see recurrence (2.11) for the number of additions made by both algorithms. Hence, the time efficiency class is $\Theta(\phi^n)$ where $\phi = (1+\sqrt{5})/2$.

   b. If an exhaustive search algorithm generates all the subsets of the coin row given before checking which of them don't include adjacent coins, the number of the subsets will be equal 2^n, which answers the question. But even the number of subsets with no adjacent coins is exponential as well. Indeed, let $S(n)$ be the number of such subsets including the empty one. They can be divided into the subsets that contain the first coin and the subsets that do not contain it. The number of the subsets of the first kind is equal to $S(n-2)$; the number of the subsets of the second kind is equal to $S(n-1)$. Hence we have the recurrence

$$S(n) = S(n-2) + S(n-1) \quad \text{for } n > 2, \quad S(1) = 2, \quad S(2) = 3.$$

   It's easy to see that the terms of the sequence $S(n)$, defined by these formulas, are nothing else but the Fibonacci numbers running two terms "ahead" of their canonical counterparts defined the initial conditions $F(0) = 0$ and $F(1) = 1$. Hence $S(n) = F(n+2) \in \Theta(\phi^{n+2}) = \Theta(\phi^n)$, which answers the question posed by the exercise.

4. The application of the dynamic programming algorithm to the instance

given yields the following table

$F[0] = 0$

n	0	1	2	3	4	5	6	7	8	9
F	0									

$F[1] = \min\{F[1-1]\} + 1 = 1$

n	0	1	2	3	4	5	6	7	8	9
F	0	1								

$F[2] = \min\{F[2-1]\} + 1 = 2$

n	0	1	2	3	4	5	6	7	8	9
F	0	1	2							

$F[3] = \min\{F[3-1],\ F[3-3]\} + 1 = 1$

n	0	1	2	3	4	5	6	7	8	9
F	0	1	2	1						

$F[4] = \min\{F[4-1],\ F[4-3]\} + 1 = 2$

n	0	1	2	3	4	5	6	7	8	9
F	0	1	2	1	2					

$F[5] = \min\{F[5-1],\ F[5-3],\ F[5-5]\} + 1 = 2$

n	0	1	2	3	4	5	6	7	8	9
F	0	1	2	1	2	1				

$F[6] = \min\{F[6-1],\ F[6-3],\ F[6-5]\} + 1 = 2$

n	0	1	2	3	4	5	6	7	8	9
F	0	1	2	1	2	1	2			

$F[7] = \min\{F[7-1],\ F[7-3],\ F[7-5]\} + 1 = 3$

n	0	1	2	3	4	5	6	7	8	9
F	0	1	2	1	2	1	2	3		

$F[8] = \min\{F[8-1],\ F[8-3],\ F[8-5]\} + 1 = 2$

n	0	1	2	3	4	5	6	7	8	9
F	0	1	2	1	2	1	2	3	2	

$F[9] = \min\{F[9-1],\ F[9-3],\ F[9-5]\} + 1 = 3$

n	0	1	2	3	4	5	6	7	8	9
F	0	1	2	1	2	1	2	3	2	**3**

Application of Algorithm *MinCoinChange* to amount $n = 9$ and coin denominations 1, 3, and 5

The minimum number of coins obtained is $F(9) = 3$. There are two optimal coin sets: $\{1, 3, 5\}$ and $\{3, 3, 3\}$.

5.

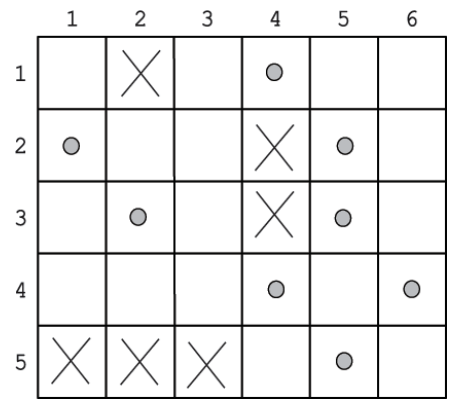

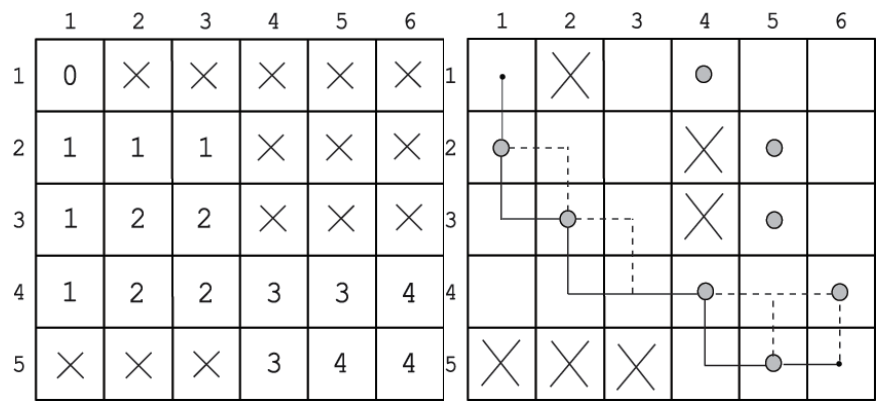

Formula (8.5) used for computing the largest number of coins that can be brought to a cell needs to be adjusted as follows. If a cell is inadmissible or has no admissible neighbors above or to the left of it, it is marked as inadmissible (if it hasn't been already marked as such) and no value is computed for it. If a cell has just one admissible neighbor above or to the left of it, only this value is used in formula (8.5). Otherwise, the algorithm proceeds filling the table exactly the same way as it's done in the section. The results of its application to the board given are shown below. The largest number of coins that can be brought by the robot to the lower

right corner is 4; there are 12 different paths for the robot to do this.

Application of the dynamic programming algorithm to the board shown in the top figure.

.

6. Let $F(n)$ be the maximum price for a given rod of length n. We have the following recurrence for its values:

$$\begin{aligned} F(n) &= \max_{1 \le j \le n} \{p_j + F(n-j)\} \quad \text{for } n > 0, \\ F(0) &= 0. \end{aligned}$$

Using this recurrence, we can fill a one-dimensional array with $n+1$ consecutive values of F. The last value, $F(n)$, will be the maximum possible price in question. Since computing each value of $F(i)$ requires i additions (and i integer subtractions), the total number of additions is equal to $1 + 2 + \cdots + n = n(n+1)/2$, making the algorithm's time efficiency quadratic. The space efficiency of the algorithm is obviously linear since it uses an additional array of $n+1$ elements.

Actual cuts yielding the maximum price can be obtained by backtracing (see the examples in Section 8.1 and the solution to Problem 5 in these exercises).

Note: The rod-cutting problem is discussed in Cormen et al. *Introduction to Algorithms, 3rd edition,* Section 15.1.

7. a. With no loss of generality, we can assume that the rook is initially located in the lower left corner of a chessboard, whose rows and columns are numbered from 1 to 8 bottom up and left to right, respectively. Let $P(i,j)$ be the number of the rook's shortest paths from square (1,1) to square (i,j) in the ith row and the jth column, where $1 \leq i,j \leq 8$. Any such path will be composed of vertical and horizontal moves directed toward the goal. Obviously, $P(i,1) = P(1,j) = 1$ for any $1 \leq i,j \leq 8$. In general, any shortest path to square (i,j) is reached either from its left neighbor, i.e., square $(i,j-1)$, or from its neighbors below, i.e., square $(i-1,j)$. Hence we have the following recurrence

$$\begin{aligned} P(i,j) &= P(i,j-1) + P(i-1,j) \quad \text{for } 1 < i,j \leq 8, \\ P(i,1) &= P(1,j) = 1 \quad \text{for } 1 \leq i,j \leq 8. \end{aligned}$$

Using this recurrence, we can compute the values of $P(i,j)$ for each square $(i.j)$ of the board. This can be done either row by row, or column by column, or diagonal by diagonal. (One can also take advantage of the board's symmetry to make the computations only for the squares either on and above or on and below the board's main diagonal.) The results are given in the diagram below:

1	8	36	120	330	792	1716	3432
1	7	28	84	210	462	924	1716
1	6	21	56	126	252	462	792
1	5	15	35	70	126	210	330
1	4	10	20	35	56	84	120
1	3	6	10	15	21	28	36
1	2	3	4	5	6	7	8
1	1	1	1	1	1	1	1

b. Any shortest path from square (1,1) to square (8,8) can be thought of as 14 consecutive moves to adjacent squares, seven of which being up while the other seven being to the right. For example, the shortest path composed of the vertical move from (1,1) to (8,1) followed by the horizontal move from (8,1) to (8,8) corresponds to the following sequence of 14 one-square moves:

$$(u,\ u,\ u,\ u,\ u,\ u,\ u,\ r,\ r,\ r,\ r,\ r,\ r,\ r),$$

where u and r stand for a move up and to the right, respectively. Hence, the total number of distinct shortest paths is equal to the number of different ways to choose seven u-positions among the total of 14 possible positions, which is equal to $C(14, 7)$.

Note: The problem is discussed in Martin Gardner's *aha!Insight*, Scientific American/W.H.Freeman, p. 10.

8. Using the standard dynamic programming technique, compute the minimum sum along a descending path from the apex to each number in the triangle. Start with the apex, for which this sum is obviously equal to the number itself. Then compute the sums moving top down and, say, left to right across the triangle's rows as follows. For any number that is either the first or the last in its row, add the sum previously computed for the adjacent number in the preceding row and the number itself; for any number that is neither the first nor the last in its row, add the smaller of the previously computed sums for the two adjacent numbers in the preceding row and the number itself. When all such sums are computed for the numbers at the base of the triangle, find the smallest among them.
The figure below illustrates the algorithm for the triangle given in the problem's statement.

```
        2                       2
      5   4                   7   6
    1   4   7               8   10  13
  8   6   9   6           16  14  19  19
        (a)                     (b)
```

Application of the dynamic programming algorithm for the minimum-sum descent problem: (a) input triangle; (b) triangle of minimum sums along descending paths with 14 being the smallest

The time efficiency of the algorithm is obviously quadratic: it spends constant time to find a minimum sum on a path to each of $n(n+1)/2$ numbers in the triangle and then needs a linear time to find the smallest among n such sums for the base of the triangle.

Note: The problem is analogous to Problem 18 on the Project Euler website at *projecteuler.net* (accessed February 14, 2011) .

9. The recurrence underlying the algorithm in question is

$$\begin{aligned} C(n,k) &= C(n-1,k-1) + C(n-1,k) \quad \text{for } n > k > 0, \\ C(n,0) &= C(n,n) = 1. \end{aligned}$$

Here is pseudocode of the dynamic programming algorithm based on these formulas.

Algorithm *Binomial*(n,k)

```
//Computes C(n,k) by the dynamic programming algorithm
//Input: A pair of nonnegative integers n ≥ k ≥ 0
//Output: The value of C(n,k)
for i ← 0 to n do
    for j ← 0 to min(i,k) do
        if  j = 0 or j = i
            C[i,j] ← 1
        else C[i,j] ← C[i−1,j−1] + C[i−1,j]
return C[n,k]
```

The algorithm computes all the binomial coefficients $C(i,j)$ for $0 \le i \le n$ and $0 \le j \le \min(i,k)$, which fill the triangular table with $k+1$ rows followed by a rectangular table with $n-k$ rows and $k+1$ columns. One addition is made to compute each binomial coefficient, except those columns 0 and k in the triangular table and those in column 0 in the rectangular table. Therefore we can compute $A(n,k)$, the total number of additions made by this algorithm in computing $C(n,k)$, as follows:

$$\begin{aligned} A(n,k) &= \sum_{i=1}^{k}\sum_{j=1}^{i-1} 1 + \sum_{i=k+1}^{n}\sum_{j=1}^{k} 1 = \sum_{i=1}^{k}(i-1) + \sum_{i=k+1}^{n} k \\ &= \frac{(k-1)k}{2} + k(n-k). \end{aligned}$$

The simple algebra yields

$$\frac{(k-1)k}{2} + k(n-k) = nk - \frac{1}{2}k^2 - \frac{1}{2}k.$$

So, we can obtain an upper bound by eliminating the negative terms:

$$nk - \frac{1}{2}k^2 - \frac{1}{2}k \leq nk \quad \text{for all } n, k \geq 0.$$

We can get a lower bound by considering $n \geq 2$ and $0 \leq k \leq n$:

$$nk - \frac{1}{2}k^2 - \frac{1}{2}k \geq nk - \frac{1}{2}nk - \frac{1}{2}k\frac{1}{2}n = \frac{1}{4}nk.$$

Hence $A(n, k) \in \Theta(nk)$, which indicates the time efficiency class of the algorithm.

The space efficiency of the above algorithm is also $\Theta(nk)$ since the computed binomial coefficients occupy their own memory cells in the rectangular table with $n+1$ rows and $k+1$ columns. Considering only the memory cells actually used by the algorithm still yields the same asymptotic class:

$$S(n, k) = \sum_{i=0}^{k}(i+1) + \sum_{i=k+1}^{n}(k+1) = \frac{(k+1)(k+2)}{2} + (k+1)(n-k) \in \Theta(nk).$$

The following algorithm uses just one-dimensional table by storing a new row of binomial coefficients over its predecessor.

Algorithm *Binomial2*(n, k)
//Computes $C(n, k)$ by the dynamic programming algorithm
//with a one-dimensional table
//Input: A pair of nonnegative integers $n \geq k \geq 0$
//Output: The value of $C(n, k)$
for $i \leftarrow 0$ **to** n **do**
  if $i \leq k$ //in the triangular part
    $T[i] \leftarrow 1$ //the diagonal element
    $u \leftarrow i - 1$ //the rightmost element to be computed
  else $u \leftarrow k$ //in the rectangular part
  //overwrite the preceding row moving right to left
  for $j \leftarrow u$ **downto** 1 **do**
    $T[j] \leftarrow T[j-1] + T[j]$
return $T[k]$

The space efficiency of *Binomial2* is obviously $\Theta(n)$.

10. After topological sorting of the digraph's vertices, the following formula for the length of the longest path to vertex u is all but obvious:

$$d_u = \max_{(v,u) \in E}\{d_v + w(v, u)\}$$

a. **Algorithm** *DagLongestPath*(G)

```
//Finds the length of a longest path in a dag
//Input: A weighted dag G = ⟨V, E⟩
//Output: The length of its longest path dmax
topologically sort the vertices of G
for every vertex v do
    d_v ← 0 //the length of the longest path to v
for every vertex v taken in topological order do
    for every vertex u such that (v, u) ∈ E do
        d_u ← max{d_v + w(v, u), d_u}
dmax ← 0
for every vertex v do
    dmax ← max{d_v, dmax}
return dmax
```

b. The dag in question will have $n+1$ vertices, placed for convenience in a row mimicking the coin row: vertex 0 for the start and the other n vertices for the coins in the order given. The start vertex will be connected to each of the other vertices; each of the coin-representing vertices will have an outgoing edge to each of the coin-representing vertices after its immediate successor. The weight of an edge will be the value of the coin represented by the vertex the edge points to.

11. We will assume that the rows and columns of a given matrix B are numbered from 1 to m and from 1 to n, respectively. Let $F(i,j)$ be the order of the largest all-zero submatrix of a given matrix B with its low right corner at (i,j). If $b_{ij}=1$, $F(i,j)=0$ according to the definition of $F(i,j)$. The nontrivial case is that of $b_{ij}=0$. In this case, one can prove that

$$\begin{aligned} F(i,j) &= \min\{F(i-1,j),\ F(i,j-1),\ F(i-1,j-1)\}+1 \ \text{ for } 1\le i\le m,\ 1\le j\le n \\ F(0,j) &= 0 \ \text{ for } 0\le j\le n \ \text{ and } \ F(i,0)=0 \ \text{ for } 0\le i\le m. \end{aligned}$$

Indeed, if $b_{ij}=0$ and at least one of $b_{i-1,j}$, $b_{i,j-1}$, and $b_{i-1,j-1}$ is 1, then $F(i,j)=1$ and $\min\{F(i-1,j),\ F(i,j-1),\ F(i-1,j-1)\}+1=1$.

Consider now the case of $b_{ij}=0$ and $F(i-1,j)=F(i,j-1)=p>0$, depicted below with b_{ij} shown in bold.

$$\begin{array}{cc} & \text{p} \\ x & \begin{array}{ccc} 0 & \cdots & 0 \end{array} \\ \text{p} \begin{array}{c} 0 \\ \vdots \\ 0 \end{array} & \begin{array}{ccc} & 0 & \\ 0 & \cdots & 0 \\ & 0 & \end{array} \begin{array}{c} \vdots \\ 0 \\ \mathbf{0} \end{array} \ \text{p} \\ & \text{p} \end{array}$$

If $x=0$, $F(i-1,j-1)\ge p$ and $\min\{F(i-1,j),\ F(i,j-1),\ F(i-1,j-1)\}+1 = p+1 = F(i,j)$. If $x=1$, $F(i-1,j-1)=p-1$ and $\min\{F(i-1,j),\ F(i,j-1),\ F(i-1,j-1)\}+1=(p-1)+1=p=F(i,j)$.

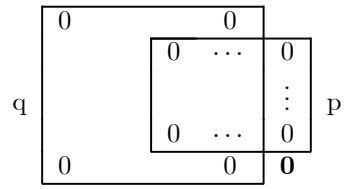

Consider the case of $b_{ij} = 0$, $F(i-1,j) = p$ and $F(i,j-1) = q$, where $p \neq q$. Without loss of generality, we assume that $p < q$.

Then $F(i-1,j-1) \geq p$ and $\min\{F(i-1,j),\, F(i,j-1),\, F(i-1,j-1)\} + 1 = p + 1 = F(i,j)$.

Using the above recurrence, one can use it to fill the $m \times n$ table of $F(i,j)$ values row by row top to bottom and each row left to write and then find the largest value in this table. Here is an example.

$$B = \begin{array}{c|cccccc} & 1 & 2 & 3 & 4 & 5 & 6 \\ \hline 1 & 0 & 0 & 1 & 0 & 0 & 0 \\ 2 & 1 & 1 & 0 & 0 & 0 & 0 \\ 3 & 0 & 0 & 1 & 0 & 0 & 0 \\ 4 & 1 & 0 & 0 & 1 & 0 & 0 \end{array} \qquad F = \begin{array}{c|ccccccc} & 0 & 1 & 2 & 3 & 4 & 5 & 6 \\ \hline 0 & 0 & 0 & 0 & 0 & 0 & 0 & 0 \\ 1 & 0 & 1 & 1 & 0 & 1 & 1 & 1 \\ 2 & 0 & 0 & 0 & 1 & 1 & 2 & 2 \\ 3 & 0 & 1 & 1 & 0 & 1 & 2 & 3 \\ 4 & 0 & 0 & 1 & 1 & 0 & 1 & 2 \end{array}$$

12. a. Let $P(i,j)$ be the probability of A winning the series if A needs i more games to win the series and B needs j more games to win the series. If team A wins the game, which happens with probability p, A will need $i-1$ more wins to win the series while B will still need j wins. If team A looses the game, which happens with probability $q = 1-p$, A will still need i wins while B will need $j-1$ wins to win the series. This leads to the recurrence

$$P(i,j) = pP(i-1,j) + qP(i,j-1) \quad \text{for } i,j > 0.$$

The initial conditions follow immediately from the definition of $P(i,j)$:

$$P(0,j) = 1 \quad \text{for } j > 0, \quad P(i,0) = 0 \quad \text{for } i > 0.$$

b. Here is the dynamic programming table in question, with its entries rounded-off to two decimal places. (It can be filled either row-by-row, or column-by-column, or diagonal-by-diagonal.)

$i \setminus j$	0	1	2	3	4
0		1	1	1	1
1	0	0.40	0.64	0.78	0.87
2	0	0.16	0.35	0.52	0.66
3	0	0.06	0.18	0.32	0.46
4	0	0.03	0.09	0.18	0.29

Thus, $P[4,4] \approx 0.29$.

c. **Algorithm** *WorldSeries*(n, p)
//Computes the odds of winning a series of n games
//Input: A number of wins n needed to win the series
// and probability p of one particular team winning a game
//Output: The probability of this team winning the series
$q \leftarrow 1 - p$
for $j \leftarrow 1$ **to** n **do**
    $P[0, j] \leftarrow 1.0$
for $i \leftarrow 1$ **to** n **do**
    $P[i, 0] \leftarrow 0.0$
    for $j \leftarrow 1$ **to** n **do**
        $P[i, j] \leftarrow p * P[i-1, j] + q * P[i, j-1]$
return $P[n, n]$

Both the time efficiency and the space efficiency are in $\Theta(n^2)$ because each entry of the $n+1$-by-$n+1$ table (except $P[0,0]$, which is not computed) is computed in $\Theta(1)$ time.

Exercises 8.2

1. a. Apply the bottom-up dynamic programming algorithm to the following instance of the knapsack problem:

item	weight	value
1	3	\$25
2	2	\$20
3	1	\$15
4	4	\$40
5	5	\$50

, capacity $W = 6$.

   b. How many different optimal subsets does the instance of part (a) have?

   c. In general, how can we use the table generated by the dynamic programming algorithm to tell whether there is more than one optimal subset for the knapsack problem's instance?

2. a. Write pseudocode of the bottom-up dynamic programming algorithm for the knapsack problem.

   b. Write pseudocode of the algorithm that finds the composition of an optimal subset from the table generated by the bottom-up dynamic programming algorithm for the knapsack problem.

3. For the bottom-up dynamic programming algorithm for the knapsack problem, prove that

   a. its time efficiency is in $\Theta(nW)$.

   b. its space efficiency is in $\Theta(nW)$.

   c. the time needed to find the composition of an optimal subset from a filled dynamic programming table is in $O(n)$.

4. a. True or false: A sequence of values in a row of the dynamic programming table for the knapsack problem is always nondecreasing.

   b. True or false: A sequence of values in a column of the dynamic programming table for the knapsack problem is always nondecreasing?

5. Design a dynamic programming algorithm for the version of the knapsack problem in which there are unlimited quantities of copies for each of the n item kinds given. Indicate the time efficiency of the algorithm.

6. Apply the memory function method to the instance of the knapsack problem given in Problem 1. Indicate the entries of the dynamic programming table that are (i) never computed by the memory function method on this instance, (ii) retrieved without a recomputation.

7. Prove that the efficiency class of the memory function algorithm for the knapsack problem is the same as that of the bottom-up algorithm (see Problem 3).

8. Give two reasons why the memory function approach is unattractive for the problem of computing a binomial coefficient.

9. $\triangleright$ Write a research report on one of the following well-known applications of dynamic programming:

   a. finding the longest common subsequence in two sequences

   b. optimal string editing

   c. minimal triangulation of a polygon

Hints to Exercises 8.2

1. a. Use formulas (8.6)–(8.7) to fill in the appropriate table, as is done for another instance of the problem in the section.

   b.–c. What would the equality of the two terms in

   $$\max\{F(i-1,j),\ v_i + F(i-1, j-w_i)\}$$

   mean?

2. a. Write pseudocode to fill the table in Fig. 8.4 (say, row by row) by using formulas (8.6)–(8.7).

   b. An algorithm for identifying an optimal subset is outlined in the section via an example.

3. How many values does the algorithm compute? How long does it take to compute one value? How many table cells need to be traversed to identify the composition of an optimal subset?

4. Use the definition of $F(i,j)$ to check whether it is always true that

   a. $F(i,j-1) \le F(i,j)$ for $1 \le j \le W$.

   b. $F(i-1,j) \le F(i,j)$ for $1 \le i \le n$.

5. The problem is similar to one of the problems discussed in Section 8.1.

6. Trace the calls of the function *MemoryKnapsack*(i,j) on the instance in question. (An application to another instance can be found in the section.)

7. The algorithm applies formula (8.6) to fill *some* of the table's cells. Why can we still assert that its efficiencies are in $\Theta(nW)$?

8. One of the reasons deals with the time efficiency; the other deals with the space efficiency.

9. n/a

Solutions to Exercises 8.2

1. a.

		capacity j						
	i	0	1	2	3	4	5	6
	0	0	0	0	0	0	0	0
$w_1 = 3,\ v_1 = 25$	1	0	0	0	25	25	25	25
$w_2 = 2,\ v_2 = 20$	2	0	0	20	25	25	45	45
$w_3 = 1,\ v_3 = 15$	3	0	15	20	35	40	45	60
$w_4 = 4,\ v_4 = 40$	4	0	15	20	35	40	55	60
$w_5 = 5,\ v_5 = 50$	5	0	15	20	35	40	55	65

The maximal value of a feasible subset is $F[5, 6] = 65$. The optimal subset is {item 3, item 5}.

b.-c. The instance has a unique optimal subset in view of the following general property: An instance of the knapsack problem has a unique optimal solution if and only if the algorithm for obtaining an optimal subset, which retraces backward the computation of $F[n, W]$, encounters no equality between $F[i-1, j]$ and $v_i + F[i-1, j-w_i]$ during its operation.

2. a. **Algorithm** *DPKnapsack*$(w[1..n], v[1..n], W)$
//Solves the knapsack problem by dynamic programming (bottom up)
//Input: Arrays $w[1..n]$ and $v[1..n]$ of weights and values of n items,
// knapsack capacity W
//Output: The table $F[0..n, 0..W]$ that contains the value of an optimal
// subset in $F[n, W]$ and from which the items of an optimal
// subset can be found
for $i \leftarrow 0$ **to** n **do** $F[i, 0] \leftarrow 0$
for $j \leftarrow 1$ **to** W **do** $F[0, j] \leftarrow 0$
for $i \leftarrow 1$ **to** n **do**
  for $j \leftarrow 1$ **to** W **do**
    if $j - w[i] \geq 0$
      $F[i, j] \leftarrow \max\{F[i-1, j],\ v[i] + F[i-1, j-w[i]]\}$
    else $F[i, j] \leftarrow F[i-1, j]$
return $F[0..n, 0..W]$

b. **Algorithm** *OptimalKnapsack*$(w[1..n], v[1..n], F[0..n, 0..W])$
//Finds the items composing an optimal solution to the knapsack problem
//Input: Arrays $w[1..n]$ and $v[1..n]$ of weights and values of n items,
// and table $F[0..n, 0..W]$ generated by
// the dynamic programming algorithm
//Output: List $L[1..k]$ of the items composing an optimal solution
$k \leftarrow 0$ //size of the list of items in an optimal solution
$j \leftarrow W$ //unused capacity

```
for i ← n downto 1 do
    if F[i, j] > F[i − 1, j]
        k ← k + 1;   L[k] ← i  //include item i
        j ← j − w[i]
return L
```

Note: In fact, we can also stop the algorithm as soon as j, the unused capacity of the knapsack, becomes 0.

3. The algorithm fills a table with $n+1$ rows and $W+1$ columns, spending $\Theta(1)$ time to fill one cell (either by applying (8.6) or (8.7). Hence, its time efficiency and its space efficiency are in $\Theta(nW)$.

   In order to identify the composition of an optimal subset, the algorithm repeatedly compares values at no more than two cells in a previous row. Hence, its time efficiency class is in $O(n)$.

4. Both assertions are true:

   a. $F(i, j-1) \leq F(i, j)$ for $1 \leq j \leq W$ is true because it simply means that the maximal value of a subset that fits into a knapsack of capacity $j-1$ cannot exceed the maximal value of a subset that fits into a knapsack of capacity j.

   b. $F(i-1, j) \leq F(i, j)$ for $1 \leq i \leq n$ is true because it simply means that the maximal value of a subset of the first $i-1$ items that fits into a knapsack of capacity j cannot exceed the maximal value of a subset of the first i items that fits into a knapsack of the same capacity j.

5. Here, the recurrence underlying the dynamic-programming algorithm is

$$\begin{aligned} F(W) &= \max_{j:\, W \geq w_j} \{F(W - w_j)\} + v_j, \\ F(W) &= 0 \text{ if } W < w_j \text{ for all } 1 \leq j \leq n. \end{aligned}$$

   Using this recurrence, the algorithm can fill the one-row table table in the same way such a table is filled for the change-making problem discussed in Section 8.1.

6. In the table below, the cells marked by a minus are the ones for which no entry is computed for the instance in question; the only nontrivial entry that is retrieved without recomputation is $(2, 1)$.

		capacity j						
	i	0	1	2	3	4	5	6
	0	0	0	0	0	0	0	0
$w_1 = 3,\ v_1 = 25$	1	0	0	0	25	25	25	25
$w_2 = 2,\ v_2 = 20$	2	0	0	20	-	-	45	45
$w_3 = 1,\ v_3 = 15$	3	0	15	20	-	-	-	60
$w_4 = 4,\ v_4 = 40$	4	0	15	-	-	-	-	60
$w_5 = 5,\ v_5 = 50$	5	0	-	-	-	-	-	65

7. Since some of the cells of a table with $n + 1$ rows and $W + 1$ columns are filled in constant time, both the time and space efficiencies are in $O(nW)$. But all the entries of the table need to be initialized (unless virtual initialization of Problem 7 in Exercises 7.1 is used); this puts them in $\Omega(nW)$. Hence, both efficiencies are in $\Theta(nW)$.

8. For the problem of computing a binomial coefficient, we know in advance which cells of the table need to be computed. Therefore unnecessary computations can be avoided by the bottom-up dynamic programming algorithm as well. Also, using the memory function method requires $\Theta(nk)$ space, whereas the bottom-up algorithm needs only $\Theta(n)$ because the next row of the table can be written over its immediate predecessor.

9. n/a

Exercises 8.3

1. Finish the computations started in the section's example of constructing an optimal binary search tree.

2. a. Why is the time efficiency of algorithm *OptimalBST* cubic?

   b. Why is the space efficiency of algorithm *OptimalBST* quadratic?

3. Write pseudocode for a linear-time algorithm that generates the optimal binary search tree from the root table.

4. Devise a way to compute the sums $\sum_{s=i}^{j} p_s$, which are used in the dynamic programming algorithm for constructing an optimal binary search tree, in constant time (per sum).

5. True or false: The root of an optimal binary search tree always contains the key with the highest search probability?

6. How would you construct an optimal binary search tree for a set of n keys if all the keys are equally likely to be searched for? What will be the average number of comparisons in a successful search in such a tree if $n = 2^k$?

7. a. Show that the number of distinct binary search trees $b(n)$ that can be constructed for a set of n orderable keys satisfies the recurrence relation

$$b(n) = \sum_{k=0}^{n-1} b(k)b(n-1-k) \quad \text{for } n > 0, \quad b(0) = 1.$$

   b. It is known that the solution to this recurrence is given by the Catalan numbers. Verify this assertion for $n = 1, 2, ..., 5$.

   c. Find the order of growth of $b(n)$. What implication does the answer to this question have for the exhaustive search algorithm for constructing an optimal binary search tree?

8. ▶ Design a $\Theta(n^2)$ algorithm for finding an optimal binary search tree.

9. ▷ Generalize the optimal binary search algorithm by taking into account unsuccessful searches.

10. Write pseudocode of a memory function for the optimal binary search tree problem. You may limit your function to finding the smallest number of key comparisons in a successful search.

11. ***Matrix chain multiplication*** Consider the problem of minimizing the total number of multiplications made in computing the product of n matrices

$$A_1 \cdot A_2 \cdot \ldots \cdot A_n$$

whose dimensions are $d_0 \times d_1$, $d_1 \times d_2, ..., d_{n-1} \times d_n$, respectively. (Assume that all intermediate products of two matrices are computed by the brute-force (definition-based) algorithm.

a. Give an example of three matrices for which the number of multiplications in $(A_1 \cdot A_2) \cdot A_3$ and $A_1 \cdot (A_2 \cdot A_3)$ differ at least by a factor 1000.

b.▷ How many different ways are there to compute the chained product of n matrices?

c.► Design a dynamic programming algorithm for finding an optimal order of multiplying n matrices.

Hints to Exercises 8.3

1. Continue applying formula (8.8) as prescribed by the algorithm.

2. a. The algorithm's time efficiency can be investigated by following the standard plan of analyzing the time efficiency of a nonrecursive algorithm.

   b. How much space do the two tables generated by the algorithm use?

3. $k = R[1, n]$ indicates that the root of an optimal tree is the kth key in the list of ordered keys $a_1, ..., a_n$. The roots of its left and right subtrees are specified by $R[1, k-1]$ and $R[k+1, n]$, respectively.

4. Use a space-for-time trade-off.

5. If the assertion were true, would we not have a simpler algorithm for constructing an optimal binary search tree?

6. The structure of the tree should simply minimize the average depth of its nodes. Do not forget to indicate a way to distribute the keys among the nodes of the tree.

7. a. Since there is a one-to-one correspondence between binary search trees for a given set of n orderable keys and the total number of binary trees with n nodes (why?), you can count the latter. Consider all the possibilities of partitioning the nodes between the left and right subtrees.

   b. Compute the values in question using the two formulas.

   c. Use the formula for the nth Catalan number and Stirling's formula for $n!$.

8. Change the bounds of the innermost loop of algorithm *OptimalBST* by exploiting the monotonicity of the root table mentioned at the end of the section.

9. Assume that $a_1, ..., a_n$ are distinct keys ordered from the smallest to the largest, $p_1, ..., p_n$ are the probabilities of searching for them, and $q_0, q_1, ..., q_n$ are probabilities of unsuccessful searches for keys in intervals $(-\infty, a_1)$, $(a_1, a_2), ..., (a_n, \infty)$, respectively; $(p_1 + \cdots + p_n) + (q_0 + \cdots + q_n) = 1$. Set up a recurrence relation similar to recurrence (8.8) for the expected number of key comparisons that takes into account both successful and unsuccessful searches.

10. See the memory function solution for the knapsack problem in Section 8.2.

11. a. It is easier to find a general formula for the number of multiplications needed for computing $(A_1 \cdot A_2) \cdot A_3$ and $A_1 \cdot (A_2 \cdot A_3)$ for matrices $A_1$with dimensions $d_0 \times d_1$, A_2 with dimensions $d_1 \times d_2$, and A_3 with dimensions

$d_2 \times d_3$ and then choose some specific values for the dimensions to get a required example.

b. You can get the answer by following the approach used for counting binary trees.

c. The recurrence relation for the optimal number of multiplications in computing $A_i \cdot \ldots \cdot A_j$ is very similar to the recurrence relation for the optimal number of comparisons in searching in a binary tree composed of keys $a_i, ..., a_j$.

Solutions to Exercises 8.3

1. The instance of the problem in question is defined by the data

key	A	B	C	D
probability	0.1	0.2	0.4	0.3

The table entries for the dynamic programming algorithm are computed as follows:

$$C[1,2] = \min \begin{array}{ll} k=1: & C[1,0]+C[2,2]+\sum_{s=1}^{2} p_s = 0+0.2+0.3 = 0.5 \\ k=2: & C[1,1]+C[3,2]+\sum_{s=1}^{2} p_s = 0.1+0+0.3 = \mathbf{0.4} \end{array} = 0.4$$

$$C[2,3] = \min \begin{array}{ll} k=2: & C[2,1]+C[3,3]+\sum_{s=2}^{3} p_s = 0+0.4+0.6 = 1.0 \\ k=3: & C[2,2]+C[4,3]+\sum_{s=2}^{3} p_s = 0.2+0+0.6 = \mathbf{0.8} \end{array} = 0.8$$

$$C[3,4] = \min \begin{array}{ll} k=3: & C[3,2]+C[4,4]+\sum_{s=3}^{4} p_s = 0+0.3+0.7 = \mathbf{1.0} \\ k=4: & C[3,3]+C[5,4]+\sum_{s=3}^{4} p_s = 0.4+0+0.7 = 1.1 \end{array} = 1.0$$

$$C[1,3] = \min \begin{array}{ll} k=1: & C[1,0]+C[2,3]+\sum_{s=1}^{3} p_s = 0+0.8+0.7 = 1.5 \\ k=2: & C[1,1]+C[3,3]+\sum_{s=1}^{3} p_s = 0.1+0.4+0.7 = 1.2 \\ k=3: & C[1,2]+C[4,3]+\sum_{s=1}^{3} p_s = 0.4+0+0.7 = \mathbf{1.1} \end{array} = 1.1$$

$$C[2,4] = \min \begin{array}{ll} k=2: & C[2,1]+C[3,4]+\sum_{s=2}^{4} p_s = 0+1.0+0.9 = 1.9 \\ k=3: & C[2,2]+C[4,4]+\sum_{s=2}^{4} p_s = 0.2+0.3+0.9 = \mathbf{1.4} \\ k=4: & C[2,3]+C[5,4]+\sum_{s=2}^{4} p_s = 0.8+0+0.9 = 1.7 \end{array} = 1.1$$

$$C[1,4] = \min \begin{array}{ll} k=1: & C[1,0]+C[2,4]+\sum_{s=1}^{s=4} p_s = 0+1.4+1.0 = 2.4 \\ k=2: & C[1,1]+C[3,4]+\sum_{s=1}^{4} p_s = 0.1+1.0+1.0 = 2.1 \\ k=3: & C[1,2]+C[4,4]+\sum_{s=1}^{4} p_s = 0.4+0.3+1.0 = \mathbf{1.7} \\ k=4: & C[1,3]+C[5,4]+\sum_{s=1}^{4} p_s = 1.1+0+1.0 = 2.1 \end{array} = 1.7$$

the main table

	0	1	2	3	4
1	0	0.1	0.4	1.1	1.7
2		0	0.2	0.8	1.4
3			0	0.4	1.0
4				0	0.3
5					0

the root table

	0	1	2	3	4
1		1	2	3	3
2			2	3	3
3				3	3
4					4
5					

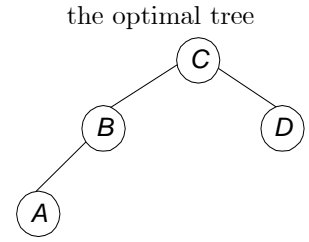

the optimal tree

2. a. The number of times the innermost loop is executed is given by the sum

$$\begin{aligned}
\sum_{d=1}^{n-1}\sum_{i=1}^{n-d}\sum_{k=i}^{i+d} 1 &= \sum_{d=1}^{n-1}\sum_{i=1}^{n-d}(i+d-i+1) = \sum_{d=1}^{n-1}\sum_{i=1}^{n-d}(d+1) \\
&= \sum_{d=1}^{n-1}(d+1)(n-d) = \sum_{d=1}^{n-1}(dn+n-d^2-d) \\
&= \sum_{d=1}^{n-1} nd + \sum_{d=1}^{n-1} n - \sum_{d=1}^{n-1} d^2 - \sum_{d=1}^{n-1} d \\
&= n\frac{(n-1)n}{2} + n(n-1) - \frac{(n-1)n(2n-1)}{6} - \frac{(n-1)n}{2} \\
&= \frac{1}{2}n^3 - \frac{2}{6}n^3 + O(n^2) \in \Theta(n^3).
\end{aligned}$$

b. The algorithm generates the $(n+1)$-by-$(n+1)$ table C and the n-by-n table R and fills about one half of each. Hence, the algorithm's space efficiency is in $\Theta(n^2)$.

3. Call *OptimalTree*$(1, n)$ below:

Algorithm *OptimalTree*(i, j)
//Input: Indices i and j of the first and last keys of a sorted list of keys
//composing the tree and table $R[1..n, 1..n]$ obtained by dynamic
//programming
//Output: Indices of nodes of an optimal binary search tree in preorder
if $i \leq j$
  $k \leftarrow R[i, j]$
  print(k)
  OptimalTree$(i, k-1)$
  OptimalTree$(k+1, j)$

4. Precompute $S_k = \sum_{s=1}^{k} p_s$ for $k = 1, 2, ..., n$ and set $S_0 = 0$. Then $\sum_{s=i}^{j} p_s$ can be found as $S_j - S_{i-1}$ for any $1 \leq i \leq j \leq n$.

5. False. Here is a simple counterexample: $A(0.3)$, $B(0.3)$, $C(0.4)$. (The numbers in the parentheses indicate the search probabilities.) The average number of comparisons in a binary search tree with C in its root is 0.3·2 + 0.3·3 + 0.4·1 = 1.9, while the average number of comparisons in the binary search tree with B in its root is 0.3·1 + 0.3·2 + 0.4·2 = 1.7.

6. The binary search tree in question should have a maximal number of nodes on each of its levels except the last one. (For simplicity, we can put all the nodes of the last level in their leftmost positions possible to make it complete.) The keys of a given sorted list can be distributed among the nodes of the binary tree by performing its in-order traversal.

   Let p/n be the probability of searching for each key, where $0 \leq p \leq 1$. The complete binary tree with 2^k nodes will have 2^i nodes on level i for $i = 0, ..., k-1$ and one node on level k. Hence, the average number of comparisons in a successful search will be given by the following formula:

$$\begin{aligned}
C(2^k) &= \sum_{i=0}^{k-1} (p/2^k)(i+1)2^i + (p/2^k)(k+1) \\
&= (p/2^k)\frac{1}{2}\sum_{i=0}^{k-1}(i+1)2^{i+1} + (p/2^k)(k+1) \\
&= (p/2^k)\frac{1}{2}\sum_{j=1}^{k} j2^j + (p/2^k)(k+1) \\
&= (p/2^k)\frac{1}{2}[(k-1)2^{k+1}+2] + (p/2^k)(k+1) \\
&= (p/2^k)[(k-1)2^k + k + 2].
\end{aligned}$$

7. a. Let $b(n)$ be the number of distinct binary trees with n nodes. If the left subtree of a binary tree with n nodes has k nodes $(0 \leq k \leq n-1)$, the right subtree must have $n-1-k$ nodes. The number of such trees is therefore $b(k)b(n-1-k)$. Hence,

$$b(n) = \sum_{k=0}^{n-1} b(k)b(n-1-k) \quad \text{for } n > 0, \quad b(0) = 1.$$

   b. Substituting the first five values of n into the formula above and into the formula for the nth Catalan number yields the following values:

n	0	1	2	3	4	5
$b(n) = c(n)$	1	1	2	5	14	42

c.

$$\begin{aligned} b(n) &= c(n) = \binom{2n}{n}\frac{1}{n+1} = \frac{(2n)!}{(n!)^2}\frac{1}{n+1} \\ &\approx \frac{\sqrt{2\pi 2n}(2n/e)^{2n}}{[\sqrt{2\pi n}(n/e)^n]^2}\frac{1}{n+1} = \frac{\sqrt{4\pi n}(2n/e)^{2n}}{2\pi n(n/e)^{2n}}\frac{1}{n+1} \\ &\approx \frac{1}{\sqrt{\pi n}}\left(\frac{2n/e}{n/e}\right)^{2n}\frac{1}{n+1} = \frac{1}{\sqrt{\pi n}}2^{2n}\frac{1}{n+1} \in \Theta(4^n n^{-3/2}). \end{aligned}$$

This implies that finding an optimal binary search tree by exhaustive search is feasible only for very small values of n and is, in general, vastly inferior to the dynamic programming algorithm.

8. The dynamic programming algorithm finds the root a_{kmin} of an optimal binary search tree for keys $a_i, ..., a_j$ by minimizing $\{C[i,k-1]+C[k+1,j]\}$ for $i \le k \le j$. As pointed out at the end of Section 8.3 (see also [KnuIII], p. 456, Exercise 27), $R[i,j-1] \le kmin \le R[i+1,j]$. This observation allows us to change the bounds of the algorithm's innermost loop to the lower bound of $R[i,j-1]$ and the upper bound of $R[i+1,j]$, respectively. The number of times the innermost loop of the modified algorithm will be executed can be estimated as suggested by Knuth (see [KnuIII], p.439):

$$\begin{aligned} \sum_{d=1}^{n-1}\sum_{i=1}^{n-d}\sum_{k=R[i,j-1]}^{R[i+1,j]} 1 &= \sum_{d=1}^{n-1}\sum_{i=1}^{n-d}\sum_{k=R[i,i+d-1]}^{R[i+1,i+d]} 1 \\ &= \sum_{d=1}^{n-1}\sum_{i=1}^{n-d}(R[i+1,i+d]-R[i,i+d-1]+1) \\ &= \sum_{d=1}^{n-1}(\sum_{i=1}^{n-d}(R[i+1,i+d]-R[i,i+d-1])+\sum_{i=1}^{n-d}1). \end{aligned}$$

By "telescoping" the first sum, we can see that all its terms except the two get cancelled to yield

$\sum_{i=1}^{n-d}(R[i+1,i+d]-R[i,i+d-1]) =$
$= (R[2,1+d]-R[1,1+d-1])$
$+(R[3,2+d]-R[2,2+d-1])$
$+ \ldots$
$+(R[n-d+1,n-d+d]-R[n-d,n-d+d-1])$
$= R[n-d+1,n]-R[1,d].$

Since the second sum $\sum_{i=1}^{n-d} 1$ is equal to $n-d$, we obtain

$$\sum_{i=1}^{n-d}(R[i+1,i+d]-R[i,i+d-1])+\sum_{i=1}^{n-d}1 = R[n-d+1,n]-R[1,d]+n-d < 2n.$$

Hence,

$$\sum_{d=1}^{n-1}\sum_{i=1}^{n-d}\sum_{k=R[i,j-1]}^{R[i+1,j]} 1 = \sum_{d=1}^{n-1}(R[n-d+1,n]-R[1,d]+n-d) < \sum_{d=1}^{n-1} 2n < 2n^2.$$

On the other hand, since $R[i+1,i+d]-R[i,i+d-1] \geq 0$,

$$\begin{aligned}\sum_{d=1}^{n-1}\sum_{i=1}^{n-d}\sum_{k=R[i,j-1]}^{R[i+1,j]} 1 &= \sum_{d=1}^{n-1}\sum_{i=1}^{n-d}(R[i+1,i+d]-R[i,i+d-1]+1) \\ &\geq \sum_{d=1}^{n-1}\sum_{i=1}^{n-d} 1 = \sum_{d=1}^{n-1}(n-d) = \frac{(n-1)n}{2} \geq \frac{1}{4}n^2 \text{ for } n \geq 2.\end{aligned}$$

Therefore, the time efficiency of the modified algorithm is in $\Theta(n^2)$.

9. Let $a_1, ...a_n$ be a sorted list of n distinct keys, p_i be a known probability of searching for key a_i for $i = 1, 2, ..., n$, and q_i be a known probability of searching (unsuccessfully) for a key between a_i and a_{i+1} for $i = 0, 1, ..., n$ (with q_0 being a probability of searching for a key smaller than a_1 and q_n being a probability of searching for a key greater than a_n). It's convenient to associate unsuccessful searches with external nodes of a binary search tree (see Section 5.3). Repeating the derivation of equation (8.11) for such a tree yields the following recurrence for the expected number of key comparisons

$$C[i,j] = \min_{i \leq k \leq j}\{C[i,k-1]+C[k+1,j]\}+\sum_{s=i}^{j} p_s + \sum_{s=i-1}^{j} q_s \quad \text{for } 1 \leq i < j \leq n$$

with the initial condition

$$C[i,i] = p_i + q_{i-1} + q_i \quad \text{for } i = 1, ..., n.$$

In all other respects, the algorithm remains the same.

10. **Algorithm** *MFOptimalBST*(i, j)
//Returns the number of comparisons in a successful search in a *BST*
//Input: Indices i, j indicating the range of keys in a sorted list of n keys
//and an array $P[1..n]$ of search probabilities used as a global variable
//Uses a global table $C[1..n+1, 0..n]$ initialized with a negative number
//Output: The average number of comparisons in the optimal BST
if $j = i - 1$ **return** 0
if $j = i$ **return** $P[i]$
if $C[i, j] < 0$
    minval $\leftarrow \infty$

for $k \leftarrow i$ **to** j **do**
$minval \leftarrow \min\{MFOptimalBST(i, k-1) + MFOptimalBST(k+1, j), minval\}$
$sum \leftarrow 0$; **for** $s \leftarrow i$ **to** j **do** $sum \leftarrow sum + P[s]$
$C[i, j] \leftarrow minval + sum$
return $C[i, j]$

Note: The first two lines of this pseudocode can be eliminated by an appropriate initialization of table C.

11. a. Multiplying two matrices of dimensions $\alpha \times \beta$ and $\beta \times \gamma$ by the definition-based algorithm requires $\alpha\beta\gamma$ multiplications. (There are $\alpha\gamma$ elements in the product, each requiring β multiplications to be computed.) If the dimensions of A_1, A_2, and A_3 are $d_0 \times d_1$, $d_1 \times d_2$, and $d_2 \times d_3$, respectively, then $(A_1 \cdot A_2) \cdot A_3$ will require

$$d_0 d_1 d_2 + d_0 d_2 d_3 = d_0 d_2 (d_1 + d_3)$$

multiplications, while $A_1 \cdot (A_2 \cdot A_3)$ will need

$$d_1 d_2 d_3 + d_0 d_1 d_3 = d_1 d_3 (d_0 + d_2)$$

multiplications. Here is a simple choice of specific values to make, say, the first of them be 1000 times larger than the second:

$$d_0 = d_2 = 10^3, \quad d_1 = d_3 = 1.$$

b. Let $m(n)$ be the number of different ways to compute a chain product of n matrices $A_1 \cdot \ldots \cdot A_n$. Any parenthesization of the chain will lead to multiplying, as the last operation, some product of the first k matrices $(A_1 \cdot \ldots \cdot A_k)$ and the last $n-k$ matrices $(A_{k+1} \cdot \ldots \cdot A_n)$. There are $m(k)$ ways to do the former, and there are $m(n-k)$ ways to do the latter. Hence, we have the following recurrence for the total number of ways to parenthesize the matrix chain of n matrices:

$$m(n) = \sum_{k=1}^{n-1} m(k) m(n-k) \quad \text{for } n > 1, \quad m(1) = 1.$$

Since parenthesizing a chain of n matrices for multiplication is very similar to constructing a binary tree of n nodes, it should come as no surprise that the above recurrence is very similar to the recurrence

$$b(n) = \sum_{k=0}^{n-1} b(k) b(n-1-k) \quad \text{for } n > 1, \quad b(0) = 1,$$

for the number of binary trees mentioned in Section 8.3. Nor is it surprising that their solutions are very similar, too: namely,

$$m(n) = b(n-1) \quad \text{for } n \geq 1,$$

where $b(n)$ is the number of binary trees with n nodes. Let us prove this assertion by mathematical induction. The basis checks immediately: $m(1) = b(0) = 1$. For the general case, let us assume that $m(k) = b(k-1)$ for all positive integers not exceeding some positive integer n (we're using the strong version of mathematical induction); we'll show that the equality holds for $n+1$ as well. Indeed,

$$\begin{aligned}
m(n+1) &= \sum_{k=1}^{n} m(k)m(n+1-k) \\
&= \text{[using the induction's assumption]} \sum_{k=1}^{n} b(k-1)b(n-k) \\
&= \text{[substituting } l = k-1\text{]} \qquad \sum_{l=0}^{n-1} b(l)b(n-1-l) \\
&= \text{[see the recurrence for } b(n)\text{]} \qquad b(n).
\end{aligned}$$

c. Let $M[i,j]$ be the optimal (smallest) number of multiplications needed for computing $A_i \cdot ... \cdot A_j$. If k is an index of the last matrix in the first factor of the last matrix product, then

$$\begin{aligned}
M[i,j] &= \max_{1 \leq k \leq j-1} \{M[i,k] + M[k+1,j] + d_{i-1}d_k d_j\} \quad \text{for } 1 \leq i < j \leq n, \\
M[i,i] &= 0.
\end{aligned}$$

This recurrence, which is quite similar to the one for the optimal binary search tree problem, suggests filling the $n+1$-by-$n+1$ table diagonal by diagonal as in the following algorithm:

Algorithm *MatrixChainMultiplication*($D[0..n]$)
//Solves matrix chain multiplication problem by dynamic programming
//Input: An array $D[0..n]$ of dimensions of n matrices
//Output: The minimum number of multiplications needed to multiply
//a chain of n matrices of the given dimensions and table $T[1..n, 1..n]$
//for obtaining an optimal order of the multiplications
for $i \leftarrow 1$ **to** n **do** $M[i,i] \leftarrow 0$
for $d \leftarrow 1$ **to** $n-1$ **do** //diagonal count
    for $i \leftarrow 1$ **to** $n-d$ **do**
        $j \leftarrow i+d$
        minval $\leftarrow \infty$
        for $k \leftarrow i$ **to** $j-1$ **do**

```
            temp ← M[i,k] + M[k+1,j] + D[i−1] * D[k] * D[j]
            if temp < minval
               minval ← temp
               kmin ← k
         T[i,j] ← kmin
return M[1,n], T
```

To find an optimal order to multiply the matrix chain, call *OptimalMultiplicationOrder*$(1, n)$ below:

```
Algorithm OptimalOrder(i,j)
//Outputs an optimal order to multiply n matrices
//Input: Indices i and j of the first and last matrices in A_i...A_j and
//          table T[1..n,1..n] generated by MatrixChainMultiplication
//Output: A_i...A_j parenthesized for optimal multiplication
if i = j
    print("A_i")
else
    k ← T[i,j]
    print("(")
    OptimalOrder(i,k)
    OptimalOrder(k+1,j)
    print(")")
```

Exercises 8.4

1. Apply Warshall's algorithm to find the transitive closure of the digraph defined by the following adjacency matrix:

$$\begin{bmatrix} 0 & 1 & 0 & 0 \\ 0 & 0 & 1 & 0 \\ 0 & 0 & 0 & 1 \\ 0 & 0 & 0 & 0 \end{bmatrix}$$

2. a. Prove that the time efficiency of Warshall's algorithm is cubic.

   b. Explain why the time efficiency of Warshall's algorithm is inferior to that of the traversal-based algorithm for sparse graphs represented by their adjacency lists.

3. Explain how to implement Warshall's algorithm without using extra memory for storing elements of the algorithm's intermediate matrices.

4. Explain how to restructure the innermost loop of the algorithm *Warshall* to make it run faster at least on some inputs.

5. Rewrite the pseudocode of Warshall's algorithm assuming that the matrix rows are represented by bit strings on which the bitwise *or* operation can be performed.

6. a. Explain how Warshall's algorithm can be used to determine whether a given digraph is a dag (directed acyclic graph). Is it a good algorithm for this problem?

   b. Is it a good idea to apply Warshall's algorithm to find the transitive closure of an undirected graph?

7. Solve the all-pairs shortest path problem for the digraph with the following weight matrix:

$$\begin{bmatrix} 0 & 2 & \infty & 1 & 8 \\ 6 & 0 & 3 & 2 & \infty \\ \infty & \infty & 0 & 4 & \infty \\ \infty & \infty & 2 & 0 & 3 \\ 3 & \infty & \infty & \infty & 0 \end{bmatrix}$$

8. Prove that the next matrix in sequence (8.8) of Floyd's algorithm can be written over its predecessor.

9. Give an example of a graph or a digraph with negative weights for which Floyd's algorithm does not yield the correct result.

10. ► Enhance Floyd's algorithm so that shortest paths themselves, not just their lengths, can be found.

11. *Jack Straws* In the game of Jack Straws, a number of plastic or wooden "straws" are dumped on the table and players try to remove them one by one without disturbing the other straws. Here, we are only concerned with if various pairs of straws are connected by a path of touching straws. Given a list of the endpoints for $n > 1$ straws (as if they were dumped on a large piece of graph paper), determine all the pairs of straws that are connected. Note that touching is connecting, but also two straws can be connected indirectly via other connected straws. [1994 East-Central Regionals of the ACM International Collegiate Programming Contest]

Hints to Exercises 8.4

1. Apply the algorithm to the adjacency matrix given as it is done in the section for another matrix.

2. a. The answer can be obtained either by considering how many values the algorithm computes or by following the standard plan for analyzing the efficiency of a nonrecursive algorithm (i.e., by setting up a sum to count its basic operation).

   b. What is the efficiency class of the traversal-based algorithm for sparse graphs represented by their adjacency lists?

3. Show that we can simply overwrite elements of $R^{(k-1)}$ with elements of $R^{(k)}$ without any other changes in the algorithm.

4. What happens if $R^{(k-1)}[i,k] = 0$?

5. Show first that formula (8.11) (from which the superscripts can be eliminated according to the solution to Problem 3)

$$r_{ij} = r_{ij} \quad \textbf{or} \quad r_{ik} \textbf{ and } r_{kj}.$$

   is equivalent to

$$\textbf{if } r_{ik} \quad r_{ij} \leftarrow r_{ij} \textbf{ or } r_{kj}.$$

6. a. What property of the transitive closure indicates a presence of a directed cycle? Is there a better algorithm for checking this?

   b. Which elements of the transitive closure of an undirected graph are equal to 1? Can you find such elements with a faster algorithm?

7. See an example of applying the algorithm to another instance in the section.

8. What elements of matrix $D^{(k-1)}$ does $d_{ij}^{(k)}$, the element in the ith row and the jth column of matrix $D^{(k)}$, depend on? Can these values be changed by the overwriting?

9. Your counterexample must contain a cycle of a negative length.

10. It will suffice to store, in a single matrix P, indices of intermediate vertices k used in updates of the distance matrices. This matrix can be initialized with all zero elements.

11. The problem can be solved by utilizing two well-known algorithms: one from computational geometry, the other dealing with graphs.

Solutions to Exercises 8.4

1. Applying Warshall's algorithm yields the following sequence of matrices (in which newly updated elements are shown in bold):

$$R^{(0)} = \begin{bmatrix} 0 & 1 & 0 & 0 \\ 0 & 0 & 1 & 0 \\ 0 & 0 & 0 & 1 \\ 0 & 0 & 0 & 0 \end{bmatrix} \qquad R^{(1)} = \begin{bmatrix} 0 & 1 & 0 & 0 \\ 0 & 0 & 1 & 0 \\ 0 & 0 & 0 & 1 \\ 0 & 0 & 0 & 0 \end{bmatrix}$$

$$R^{(2)} = \begin{bmatrix} 0 & 1 & \mathbf{1} & 0 \\ 0 & 0 & 1 & 0 \\ 0 & 0 & 0 & 1 \\ 0 & 0 & 0 & 0 \end{bmatrix} \qquad R^{(3)} = \begin{bmatrix} 0 & 1 & 1 & \mathbf{1} \\ 0 & 0 & 1 & \mathbf{1} \\ 0 & 0 & 0 & 1 \\ 0 & 0 & 0 & 0 \end{bmatrix}$$

$$R^{(4)} = \begin{bmatrix} 0 & 1 & 1 & 1 \\ 0 & 0 & 1 & 1 \\ 0 & 0 & 0 & 1 \\ 0 & 0 & 0 & 0 \end{bmatrix} = T$$

2. a. For a graph with n vertices, the algorithm computes n matrices $R^{(k)}$ $(k = 1, 2, ..., n)$, each of which has n^2 elements. Hence, the total number of elements to be computed is n^3. Since computing each element takes constant time, the time efficiency of the algorithm is in $\Theta(n^3)$.

   b. Since one *DFS* or *BFS* traversal of a graph with n vertices and m edges, which is represented by its adjacency lists, takes $\Theta(n + m)$ time, doing this n times takes $n\Theta(n+m) = \Theta(n^2+nm)$ time. For sparse graphs (i.e., if $m \in O(n)$), $\Theta(n^2 + nm) = \Theta(n^2)$, which is more efficient than the $\Theta(n^3)$ time efficiency of Warshall's algorithm.

3. The algorithm computes the new value to be put in the ith row and the jth column by the formula

$$R^{(k)}[i, j] = R^{(k-1)}[i, j] \textbf{ or } (R^{(k-1)}[i, k] \textbf{ and } R^{(k-1)}[k, j]).$$

   The formula implies that all the elements in the kth row and all the elements in the kth column never change on the kth iteration, i.e., while computing elements of $R^{(k)}$ from elements of $R^{(k-1)}$. (Substitute k for i and k for j, respectively, into the formula to verify these assertions.) Hence, the new value of the element in the ith row and the jth column, $R^{(k)}[i, j]$, can be written over its old value $R^{(k-1)}[i, j]$ for every i, j.

4. If $R^{(k-1)}[i,k] = 0$,

$$R^{(k)}[i,j] = R^{(k-1)}[i,j] \textbf{ or } (R^{(k-1)}[i,k] \textbf{ and } R^{(k-1)}[k,j]) = R^{(k-1)}[i,j],$$

and hence the innermost loop need not be executed. And, since $R^{(k-1)}[i,k]$ doesn't depend on j, its comparison with 0 can be done outside the j loop. This leads to the following implementation of Warshall's algorithm:

Algorithm *Warshall*2($A[1..n, 1..n]$)
//Implements Warshall's algorithm with a more efficient innermost loop
//Input: The adjacency matrix A of a digraph with n vertices
//Output: The transitive closure of the digraph in place of A
for $k \leftarrow 1$ **to** n **do**
    for $i \leftarrow 1$ **to** n **do**
        if $A[i,k]$
            for $j \leftarrow 1$ **to** n **do**
                if $A[k,j]$
                $A[i,j] \leftarrow 1$
return A

5. First, it is easy to check that

$$r_{ij} \leftarrow r_{ij} \;\; \textbf{or} \;\; (r_{ik} \textbf{ and } r_{kj}).$$

is equivalent to

$$\textbf{if } r_{ik} \;\; r_{ij} \leftarrow r_{ij} \textbf{ or } r_{kj}$$

Indeed, if $r_{ik} = 1$ (i.e., **true**),

$$r_{ij} \textbf{ or } (r_{ik} \textbf{ and } r_{kj}) = r_{ij} \textbf{ or } r_{kj},$$

which is exactly the value assigned to r_{ij} by the **if** statement as well. If $r_{ik} = 0$ (i.e., **false**),

$$r_{ij} \textbf{ or } (r_{ik} \textbf{ and } r_{kj}) = r_{ij},$$

i.e., the new value of r_{ij} will be the same as its previous value—exactly, the result we obtain by executing the **if** statement.

Here is the algorithm that exploits this observation and the bitwise *or* operation applied to matrix rows:

Algorithm *Warshall*3($A[1..n, 1..n]$)
//Implements Warshall's algorithm for computing the transitive closure
//with the bitwise *or* operation on matrix rows
//Input: The adjacency matrix A of a digraph
//Output: The transitive closure of the digraph in place of A
for $k \leftarrow 1$ **to** n **do**

```
    for i ← 1 to n do
        if A[i, k]
            row[i] ← row[i] bitwiseor row[k]  //rows of matrix A
return A
```

6. a. With the book's definition of the transitive closure (which considers only nontrivial paths of a digraph), a digraph has a directed cycle if and only if its transitive closure has a 1 on its main diagonal. The algorithm that finds the transitive closure by applying Warshall's algorithm and then checks the elements of its main diagonal is cubic. This is inferior to the quadratic algorithms for checking whether a digraph represented by its adjacency matrix is a dag, which were discussed in Section 4.2.

   b. No. If T is the transitive closure of an undirected graph, $T[i, j] = 1$ if and only if there is a nontrivial path from the ith vertex to the jth vertex. If $i \neq j$, this is the case if and only if the ith vertex and the jth vertex belong to the same connected component of the graph. Thus, one can find the elements outside the main diagonal of the transitive closure that are equal to 1 by a depth-first search or a breadth-first search traversal, which is faster than applying Warshall's algorithm. If $i = j$, $T[i, i] = 1$ if and only if the ith vertex is not isolated, i.e., if it has an edge to at least one other vertex of the graph. Isolated vertices, if any, can be easily identified by the graph's traversal as one-node connected components of the graph.

7. Applying Floyd's algorithm to the given weight matrix generates the following sequence of matrices:

$$D^{(0)} = \begin{bmatrix} 0 & 2 & \infty & 1 & 8 \\ 6 & 0 & 3 & 2 & \infty \\ \infty & \infty & 0 & 4 & \infty \\ \infty & \infty & 2 & 0 & 3 \\ 3 & \infty & \infty & \infty & 0 \end{bmatrix} \qquad D^{(1)} = \begin{bmatrix} 0 & 2 & \infty & 1 & 8 \\ 6 & 0 & 3 & 2 & \mathbf{14} \\ \infty & \infty & 0 & 4 & \infty \\ \infty & \infty & 2 & 0 & 3 \\ 3 & \mathbf{5} & \infty & \mathbf{4} & 0 \end{bmatrix}$$

$$D^{(2)} = \begin{bmatrix} 0 & 2 & \mathbf{5} & 1 & 8 \\ 6 & 0 & 3 & 2 & 14 \\ \infty & \infty & 0 & 4 & \infty \\ \infty & \infty & 2 & 0 & 3 \\ 3 & 5 & \mathbf{8} & 4 & 0 \end{bmatrix} \qquad D^{(3)} = \begin{bmatrix} 0 & 2 & 5 & 1 & 8 \\ 6 & 0 & 3 & 2 & 14 \\ \infty & \infty & 0 & 4 & \infty \\ \infty & \infty & 2 & 0 & 3 \\ 3 & 5 & 8 & 4 & 0 \end{bmatrix}$$

$$D^{(4)} = \begin{bmatrix} 0 & 2 & \mathbf{3} & 1 & \mathbf{4} \\ 6 & 0 & 3 & 2 & \mathbf{5} \\ \infty & \infty & 0 & 4 & \mathbf{7} \\ \infty & \infty & 2 & 0 & 3 \\ 3 & 5 & \mathbf{6} & 4 & 0 \end{bmatrix} \qquad D^{(5)} = \begin{bmatrix} 0 & 2 & 3 & 1 & 4 \\ 6 & 0 & 3 & 2 & 5 \\ \mathbf{10} & \mathbf{12} & 0 & 4 & 7 \\ \mathbf{6} & \mathbf{8} & 2 & 0 & 3 \\ 3 & 5 & 6 & 4 & 0 \end{bmatrix} = D$$

8. The formula
$$d_{ij}^{(k)} = \min\{d_{ij}^{(k-1)},\ d_{ik}^{(k-1)} + d_{kj}^{(k-1)}\}$$
implies that the value of the element in the ith row and the jth column of matrix $D^{(k)}$ is computed from its own value and the values of the elements in the ith row and the kth column and in the kth row and the jth column in the preceding matrix $D^{(k-1)}$. The latter two cannot change their values when the elements of $D^{(k)}$ are computed because of the formulas
$$d_{ik}^{(k)} = \min\{d_{ik}^{(k-1)},\ d_{ik}^{(k-1)} + d_{kk}^{(k-1)}\} = \min\{d_{ik}^{(k-1)},\ d_{ik}^{(k-1)} + 0\} = d_{ik}^{(k-1)}$$
and
$$d_{kj}^{(k)} = \min\{d_{kj}^{(k-1)},\ d_{kk}^{(k-1)} + d_{kj}^{(k-1)}\} = \min\{d_{kj}^{(k-1)},\ 0 + d_{kj}^{(k-1)}\} = d_{kj}^{(k-1)}.$$
(Note that we took advantage of the fact that the elements d_{kk} on the main diagonal remain 0's. This can be guaranteed only if the graph doesn't contain a cycle of a negative length.)

9.

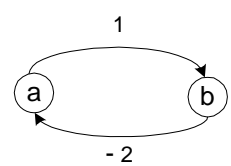

As a simple counterexample, one can suggest the following digraph:

Floyd's algorithm will yield:
$$D^{(0)} = \begin{bmatrix} 0 & 1 \\ -2 & 0 \end{bmatrix} \qquad D^{(1)} = \begin{bmatrix} 0 & 1 \\ -2 & -1 \end{bmatrix} \qquad D^{(2)} = \begin{bmatrix} -1 & 0 \\ -3 & -2 \end{bmatrix}$$
None of the four elements of the last matrix gives the correct value of the shortest path, which is, in fact, $-\infty$ because repeating the cycle enough times makes the length of a path arbitrarily small.

Note: Floyd's algorithm can be used for detecting negative-length cycles, but the algorithm should be stopped as soon as it generates a matrix with a negative element on its main diagonal.

10. As pointed out in the hint to this problem, Floyd's algorithm should be enhanced by recording in an n-by-n matrix index k of an intermediate vertex causing an update of the distance matrix. This is implemented in the pseudocode below:

Algorithm *FloydEnhanced*$(W[1..n, 1..n])$

```
//Input: The weight matrix W of a graph or a digraph
//Output: The distance matrix D[1..n, 1..n] and
//        the matrix of intermediate updates P[1..n, 1..n]
D ← W
for i ← 1 to n do
    for j ← 1 to n do
        P[i, j] ← 0 //initial mark
for k ← 1 to n do
    for i ← 1 to n do
        for j ← 1 to n do
            if D[i, k] + D[k, j] < D[i, j]
               D[i, j] ← D[i, k] + D[k, j]}
               P[i, j] ← k
```

For example, for the digraph in Fig. 8.7 whose vertices are numbered from 1 to 4, matrix P will be as follows:

$$P = \begin{bmatrix} 0 & 3 & 0 & 3 \\ 0 & 0 & 1 & 3 \\ 4 & 0 & 0 & 0 \\ 0 & 3 & 1 & 0 \end{bmatrix}.$$

The list of intermediate vertices on the shortest path from vertex i to vertex j can be then generated by the call to the following recursive algorithm, provided $D[i, j] < \infty$:

```
Algorithm ShortestPath(i, j, P[1..n, 1..n])
//The algorithm prints out the list of intermediate vertices of
//a shortest path from the ith vertex to the jth vertex
//Input: Endpoints i and j of the shortest path desired;
//       matrix P of updates generated by Floyd's algorithm
//Output: The list of intermediate vertices of the shortest path
//        from the ith vertex to the jth vertex
k ← P[i, j]
if k ≠ 0
    ShortestPath(i, k)
    print(k)
    ShortestPath(k, j)
```

11. First, for each pair of the straws, determine whether the straws intersect. (Although this can be done in $n \log n$ time by a sophisticated algorithm, the quadratic brute-force algorithm would do because of the quadratic efficiency of the subsequent step; both geometric algorithms can be found, e.g., in R. Sedgewick's "Algorithms," Addison-Wesley, 1988.) Record the obtained information in a boolean $n \times n$ matrix, which must be symmetric. Then find the transitive closure of this matrix in n^2 time by DFS or BFS (see the solution to Problem 6b in these exercises).

This file contains the exercises, hints, and solutions for Chapter 9 of the book "Introduction to the Design and Analysis of Algorithms," 3rd edition, by A. Levitin. The problems that might be challenging for at least some students are marked by $\triangleright$; those that might be difficult for a majority of students are marked by $\blacktriangleright$.

Exercises 9.1

1. Write pseudocode of the greedy algorithm for the change-making problem, with an amount n and coin denominations $d_1 > d_2 > \cdots > d_m$ as its input. What is the time efficiency class of your algorithm?

2. Design a greedy algorithm for the assignment problem (see Section 3.4). Does your greedy algorithm always yield an optimal solution?

3. *Job scheduling* Consider the problem of scheduling n jobs of known durations $t_1, ..., t_n$ for execution by a single processor. The jobs can be executed in any order, one job at a time. You want to find a schedule that minimizes the total time spent by all the jobs in the system. (The time spent by one job in the system is the sum of the time spent by this job in waiting plus the time spent on its execution.)
   Design a greedy algorithm for this problem. Does the greedy algorithm always yield an optimal solution?

4. *Compatible intervals* Given n open intervals $(a_1,\ b_1)$, $(a_2,\ b_2), ..., (a_n,\ b_n)$ on the real line, each representing start and end times of some activity requiring the same resource, the task is to find the largest number of these intervals so that no two of them overlap. Investigate the three greedy algorithms based on

   (a) earliest start first

   (b) shortest duration first

   (c) $\blacktriangleright$ earliest finish first
   For each of the three algorithms, either prove that the algorithm always yields an optimal solution or give a counterexample showing this not to be the case.

5. *Bridge crossing revisited* Consider the generalization of the bridge crossing puzzle (Problem 2 in Exercises 1.2) in which we have $n > 1$ people whose bridge crossing times are $t_1,\ t_2, ..., t_n$. All the other conditions of the problem remain the same: at most two people at the time can cross the bridge (and they move with the speed of the slower of the two) and they must carry with them the only flashlight the group has.
   Design a greedy algorithm for this problem and find how long it will take to cross the bridge by using this algorithm. Does your algorithm yields a minimum crossing time for every instance of the problem? If it does—prove it, if it does not—find an instance with the smallest number of people for which this happens.

6. ▷ *Averaging down* There are $n > 1$ identical vessels, one of them with W pints of water and the others empty. You are allowed to perform the following operation: take two of the vessels and split the total amount of water in them equally between them. The object is to achieve a minimum amount of water in the vessel containing all the water in the initial set up by a sequence of such operations. What is the best way to do this?

7. *Rumor spreading* There are n people, each in possession of a different rumor. They want to share all the rumors with each other by sending electronic messages. Assume that a sender includes all the rumors he or she knows at the time the message is sent and that a message may only have one addressee.
   Design a greedy algorithm that always yields the minimum number of messages they need to send to guarantee that everyone of them gets all the rumors.

8. *Bachet's problem of weights* Find an optimal set of n weights $\{w_1, w_2, ..., w_n\}$ so that it would be possible to weigh on a balance scale any integer load in the largest possible range from 1 to W, provided

   a.▷ weights can be put only on the free cup of the scale.

   b.▶ weights can be put on both cups of the scale.

9. a.

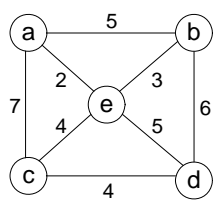

Apply Prim's algorithm to the following graph. Include in the priority queue all the vertices not already in the tree.

   b.

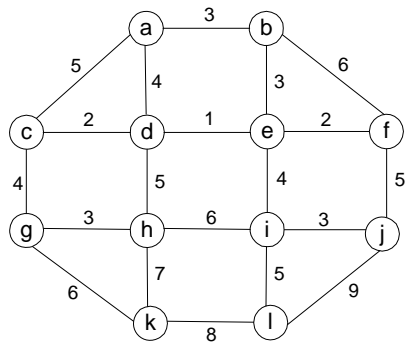

Apply Prim's algorithm to the following graph. Include in the priority queue only the fringe vertices (the vertices not in the current tree which

are adjacent to at least one tree vertex).

10. The notion of a minimum spanning tree is applicable to a connected weighted graph. Do we have to check a graph's connectivity before applying Prim's algorithm or can the algorithm do it by itself?

11. Does Prim's algorithm always work correctly on graphs with negative edge weights?

12. Let T be a minimum spanning tree of graph G obtained by Prim's algorithm. Let G_{new} be a graph obtained by adding to G a new vertex and some edges, with weights, connecting the new vertex to some vertices in G. Can we construct a minimum spanning tree of G_{new} by adding one of the new edges to T? If you answer yes, explain how; if you answer no, explain why not.

13. a. How can we use Prim's algorithm to find a spanning tree of a connected graph with no weights on its edges?

    b. Is it a good algorithm for this problem?

14. $\triangleright$ Prove that any weighted connected graph with distinct weights has exactly one minimum spanning tree.

15. Outline an efficient algorithm for changing an element's value in a min-heap. What is the time efficiency of your algorithm?

Hints to Exercises 9.1

1. You may use integer divisions in your algorithm.

2. You can apply the greedy approach either to each of its rows (or columns) or the entire cost matrix.

3. Considering the case of two jobs might help. Of course, after forming a hypothesis, you will have to either prove the algorithm's optimality for an arbitrary input or find a specific counterexample showing this not to be the case.

4. Only the earliest-finish-first algorithm always yields an optimal solution.

5. Simply apply the greedy approach to the situation at hand. You may assume that $t_1 \leq t_2 \leq \cdots \leq t_n$.

6. Think the minimum positive amount of water among all the vessels in their current state.

7. The minimum number of messages for $n = 4$ is six.

8. For both versions of the problem, it is not difficult to get to a hypothesis about the solution's form after considering the cases of $n = 1, 2$, and 3. It is proving the solutions' optimality that is at the heart of this problem.

9. a. Trace the algorithm for the graph given. An example can be found in the text of the section.

   b. After the next fringe vertex is added to the tree, add all the unseen vertices adjacent to it to the priority queue of fringe vertices.

10. Applying Prim's algorithm to a weighted graph that is not connected should help in answering this question.

11. Check whether the proof of the algorithm's correctness is valid for negative edge weights.

12. The answer is "no." Give a counterexample.

13. Since Prim's algorithm needs weights on a graph's edges, some weights have to be assigned. As to the second question, think of other algorithms that can solve this problem.

14. Strictly speaking, the wording of the question asks you to prove two things: the fact that at least one minimum spanning tree exists for any weighted connected graph and the fact that a minimum spanning tree is unique if all the weights are distinct numbers. The proof of the former stems from the obvious observation about finiteness of the number of spanning trees for a weighted connected graph. The proof of the latter can be obtained by repeating the correctness proof of Prim's algorithm with a minor adjustment at the end.

15. Consider two cases: the key's value was decreased (this is the case needed for Prim's algorithm) and the key's value was increased.

Solutions to Exercises 9.1

1. **Algorithm** *Change*$(n, D[1..m])$
   //Implements the greedy algorithm for the change-making problem
   //Input: A nonnegative integer amount n and
   // a decreasing array of coin denominations D
   //Output: Array $C[1..m]$ of the number of coins of each denomination
   // in the change or the "no solution" message
   for $i \leftarrow 1$ **to** m **do**
   $C[i] \leftarrow \lfloor n/D[i] \rfloor$
   $n \leftarrow n \bmod D[i]$
   if $n = 0$ **return** C
   else return "no solution"

   The algorithm's time efficiency is in $\Theta(m)$. (We assume that integer divisions take a constant time no matter how big dividends are.) Note also that if we stop the algorithm as soon as the remaining amount becomes 0, the time efficiency will be in $O(m)$.

2. a. The row-by-row version: Starting with the first row and ending with the last row of the cost matrix, select the smallest element in that row which is not in a previously marked column. After such an element is selected, mark its column to prevent selecting another element from the same column.

   The all-matrix version: Repeat the following operation n times. Select the smallest element in the unmarked rows and columns of the cost matrix and then mark its row and column.

   b. Neither of the versions always yields an optimal solution. Here is a simple counterexample:

$$C = \begin{bmatrix} 1 & 2 \\ 2 & 100 \end{bmatrix}$$

3. a. Sort the intervals in nondecreasing order of their execution time and execute them in that order.

   b. Yes, this greedy algorithm always yields an optimal solution.
   Indeed, for any ordering (i.e., permutation) of the jobs i_1, $i_2, ...,$ i_n, the total time in the system is given by the formula

$$t_{i_1} + (t_{i_1} + t_{i_2}) + ... + (t_{i_1} + t_{i_2} + \cdots + t_{i_n}) = nt_{i_1} + (n-1)t_{i_2} + \cdots + t_{i_n}.$$

Thus, we have a sum of numbers n, $n-1$,...,1 multiplied by "weights" t_1, t_2, ...t_n assigned to the numbers in some order. To minimize such a sum, we have to assign smaller t's to larger numbers. In other words, the jobs should be executed in nondecreasing order of their execution time.

Here is a more formal proof of this fact. We will show that if jobs are executed in some order $i_1, i_2, ..., i_n$, in which $t_{i_k} > t_{i_{k+1}}$ for some k, then the total time in the system for such an ordering can be decreased. (Hence, no such ordering can be an optimal solution.) Let us consider the other job ordering, which is obtained by swapping the jobs k and $k+1$. Obviously, the time in the systems will remain the same for all but these two jobs. Therefore, the difference between the total time in the system for the new ordering and the one before the swap will be

$$\begin{aligned} & [(\sum_{j=1}^{k-1} t_{i_j} + t_{i_{k+1}}) + (\sum_{j=1}^{k-1} t_{i_j} + t_{i_{k+1}} + t_{i_k})] - [(\sum_{j=1}^{k-1} t_{i_j} + t_{i_k}) + (\sum_{j=1}^{k-1} t_{i_j} + t_{i_k} + t_{i_{k+1}})] \\ = \quad & t_{i_{k+1}} - t_{i_k} < 0. \end{aligned}$$

4. a. The greedy algorithm based on earliest start first doesn't always yield an optimal solution as the following counterexample shows: (0, 5), (1, 2), (3, 4). Selecting (0, 5) first makes selection of the other two intervals impossible, whereas the optimal solution comprises both of them.

   b. The greedy algorithm based on shortest duration first doesn't always yield an optimal solution as the following counterexample shows: (0, 4), (3, 6), (5, 9). Selecting (3, 6) first makes selection of the other two intervals impossible, whereas the optimal solution comprises both of them.

   c. The greedy algorithm based on earliest finish first does always yield an optimal solution. Let $I_1 = (a_{i_1}, b_{i_1}), ..., I_k = (a_{i_k}, b_{i_k})$ be k intervals composing such a solution,.listed in the order they are added by the algorithm, i.e., $b_{i_1} < \cdots < b_{i_k}$ and hence, since the intervals don't intersect, $a_{i_1} < \cdots < a_{i_k}$. Let $J_1 = (a_{j_1}, b_{j_1}), ..., J_m = (a_{j_m}, b_{j_m})$ be an optimal solution where $b_{j_1} < \cdots < b_{j_m}$ and hence $a_{j_1} < \cdots < a_{j_m}$. We need to show that $k = m$.
   First, we'll prove by induction that the earliest-finish-first algorithm does at least as well as the optimal after each of its iterations, i.e., $b_{i_r} \leq b_{j_r}$ for every $r = 1, ..., k$. For $r = 1$, this assertion follows immediately from the definition of the earliest-finish-first algorithm. Now let $r > 1$; we assume that $b_{i_{r-1}} \leq b_{j_{r-1}}$ to prove that $b_{i_r} \leq b_{j_r}$. Since $b_{j_{r-1}} \leq a_{j_r}$ and, by the inductive assumption, $b_{i_{r-1}} \leq b_{j_{r-1}}$, we have $b_{i_{r-1}} \leq a_{j_r}$. Thus interval J_r is available for selection by the earliest-finish-first algorithm on its rth iteration, which implies that $b_{i_r} \leq b_{j_r}$.

Now we'll complete the proof by showing by contradiction that $k = m$. If $m > k$, we can use the proved above inequality for $r = k$ to get $b_{i_k} \leq b_{j_k}$ Since $m > k$, there is an interval $J_{k+1} = (a_{j_{k+1}}, b_{j_{k+1}})$ such that $a_{j_{k+1}} \geq b_{j_k} \geq b_{i_k}$. Hence J_{k+1} would have to be used by the earliest-finish-first algorithm in addition to $I_1, ..., I_k$.
Note: The proof follows the one given by Kleinberg and Tardosh in Sec. 4.1 of their book [Kle06].

5. Repeat the following step $n-2$ times: Send to the other side the pair of two fastest remaining persons and then return the flashlight with the fastest person. Finally, send the remaining two people together. Assuming that $t_1 \leq t_2 \leq ... \leq t_n$, the total crossing time will be equal to

$$(t_2+t_1)+(t_3+t_1)+\cdots+(t_{n-1}+t_1)+t_n = \sum_{i=2}^{n} t_i+(n-2)t_1 = \sum_{i=1}^{n} t_i+(n-3)t_1.$$

Note: For an algorithm that always yields a minimal crossing time, see Günter Rote, "Crossing the Bridge at Night," *EATCS Bulletin,* vol. 78 (October 2002), 241–246.

The solution to the instance of Problem 2 in Exercises 1.2 shows that the greedy algorithm doesn't always yield the minimal crossing time for $n > 3$. No smaller counterexample can be given as a simple exhaustive check for $n = 3$ demonstrates. (The obvious solution for $n = 2$ is the one generated by the greedy algorithm as well.)

6. Averaging the amount of water in the nonempty vessel successively with each of the $n - 1$ empty vessels, leaves $W/2^{n-1}$ pints in it. This is the minimum amount of water achievable for that vessel. Indeed, consider m, the minimum positive amount of water among all the vessels in their current state. (Initially, $m = W$ and our goal is to minimize it.) Since the average of two numbers is always greater than or equal to the smaller of the two, the value of m can be decreased by the averaging operation only if this operation involves a vessel containing m pints and an empty vessel. After repeating the averaging operation with each empty vessel, no empty vessel will remain making an increase in m impossible. Hence, the ultimate minimal value of m we can get here is equal to $W/2^{n-1}$ pints.

Note: The puzzle was included, in a different wording, in the exercises to the article on monovariants in the Russian magazine *Kvant* (no. 7, 1989, 63–68).

7. There are several ways to accomplish the task by sending $2n-2$ messages, which is the minimum. In particular, this can be done by the following greedy algorithm that seeks to increase as much as possible the total number of known rumors after each message sent. Number the persons from 1

to n and send the first $n-1$ messages as follows: from 1 to 2, from 2 to 3, and so on until the message combining the rumors initially known to persons 1, 2, ..., $n-1$ is sent to person n. Then send the message combining all the n rumors from person n to persons 1, 2, ..., $n-1$.

The fact that $2n-2$ messages is the smallest number needed to solve the puzzle stems from the fact that an increase of the number of persons by one requires at least two extra messages: to and from the extra person—exactly what the above algorithms provides.

8. a. Let's apply the greedy approach to the first few instances of the problem in question. For $n=1$, we have to use $w_1=1$ to balance weight 1. For $n=2$, we simply add $w_2=2$ to balance the first previously unattainable weight of 2. The weights $\{1,2\}$ can balance every integral weights up to their sum 3. For $n=3$, in the spirit of greedy thinking, we take the next previously unattainable weight: $w_3=4$. The three weights $\{1,2,4\}$ allow to weigh any integral load l between 1 and their sum 7, with l's binary expansion indicating the weights needed for load l:

load l	1	2	3	4	5	6	7
l's binary expansion	1	10	11	100	101	110	111
weights for load l	1	2	2+1	4	4+1	4+2	4+2+1

Generalizing these observations, we should hypothesize that for any positive integer n the set of consecutive powers of 2 $\{w_i=2^{i-1}\colon i=1,2,...n\}$ makes it possible to balance every integral load in the largest possible range, which is up to and including $\sum_{i=1}^{n} 2^{i-1}=2^n-1$. The fact that every integral weight l in the range$1 \le l \le 2^n-1$ can be balanced with this set of weights follows immediately from the binary expansion of l, which yields the weights needed for weighing l. (Note that we can obtain the weights needed for a given load l by applying to it the greedy algorithm for the change-making problem with denominations $d_i=2^{i-1}$, $i=1,2,...n$.)

In order to prove that no set of n weights can cover a larger range of consecutive integral loads, it will suffice to note that there are just 2^n-1 nonempty selections of n weights and, hence, no more than 2^n-1 sums they yield. Therefore, the largest range of consecutive integral loads they can cover cannot exceed 2^n-1.

Note: Alternatively, to prove that no set of n weights can cover a larger range of consecutive integral loads, we can prove by induction on i that if any multiset of n weights $\{w_i\colon i=1,...,n\}$—which we can assume without loss of generality to be sorted in nondecreasing order—can balance every integral load starting with 1, then $w_i \le 2^{i-1}$ for $i=1,2,...,n$. The basis checks out immediately: w_1 must be 1, which is equal to 2^{1-1}. For the general case, assume that $w_k \le 2^{k-1}$ for every $1 \le k < i$. The largest weight the first $i-1$ weights can balance is $\sum_{k=1}^{i-1} w_k \le \sum_{k=1}^{i-1} 2^{k-1} = 2^{i-1}-1$.

If w_i were larger than 2^i, then this load could have been balanced neither with the first $i-1$ weights (which are too light even taken together) nor with the weights $w_i \leq \cdots \leq w_n$ (which are heavier than 2^i even individually). Hence, $w_i \leq 2^{i-1}$, which completes the proof by induction. This immediately implies that no n weights can balance every integral load up to the upper limit larger than $\sum_{i=1}^{n} w_i \leq \sum_{i=1}^{n} 2^{i-1} = 2^n - 1$, the limit attainable with the consecutive powers of 2 weights.

b. If weights can be put on both cups of the scale, then a larger range can be reached with n weights for $n > 1$. (For $n = 1$, the single weight still needs to be 1, of course.) The weights $\{1, 3\}$ enable weighing of every integral load up to 4; the weights $\{1, 3, 9\}$ enable weighing of every integral load up to 13, and, in general, the weights $\{w_i = 3^{i-1}\colon\ i = 1, 2, ..., n\}$ enable weighing of every integral load up to and including their sum of $\sum_{i=1}^{n} 3^{i-1} = (3^n - 1)/2$. A load's expansion in the ternary system indicates the weights needed. If the ternary expansion contains only 0's and 1's, the load requires putting the weights corresponding to the 1's on the opposite cup of the balance. If the ternary expansion of load l, $l \leq (3^n - 1)/2$, contains one or more 2's, we can replace each 2 by (3-1) to represent it in the form

$$l = \sum_{i=1}^{n} \beta_i 3^{i-1}, \text{ where } \beta_i \in \{0, 1, -1\}, \ \ n = \lceil \log_3(l+1) \rceil.$$

In fact, every positive integer can be uniquely represented in this form, obtained from its ternary expansion as described above. For example,

$$\begin{aligned} 5 &= 12_3 = 1 \cdot 3^1 + 2 \cdot 3^0 = 1 \cdot 3^1 + (3-1) \cdot 3^0 = 2 \cdot 3^1 - 1 \cdot 3^0 \\ &= (3-1) \cdot 3^1 - 1 \cdot 3^0 = 1 \cdot 3^2 - 1 \cdot 3^1 - 1 \cdot 3^0. \end{aligned}$$

(Note that if we start with the rightmost 2, after a simplification, the new rightmost 2, if any, will be at some position to the left of the starting one. This proves that after a finite number of such replacements, we will be able to eliminate all the 2's.) Using the representation $l = \sum_{i=1}^{n} \beta_i 3^{i-1}$, we can weigh load l by placing all the weights $w_i = 3^{i-1}$ for negative β_i's along with the load on one cup of the scale and all the weights $w_i = 3^{i-1}$ for positive β_i's on the opposite cup.

Now we'll prove that no set of n weights can cover a larger range of consecutive integral loads than $(3^n - 1)/2$. Each of the n weights can be either put on the left cup of the scale, or put on the right cup, or not to be used at all. Hence, there are $3^n - 1$ possible arrangements of the weights on the scale, with each of them having its mirror image (where all the weights are switched to the opposite pan of the scale). Eliminating this symmetry, leaves us with
just $(3^n - 1)/2$ arrangements, which can weight at most $(3^n - 1)/2$ different

integral loads. Therefore, the largest range of consecutive integral loads they can cover cannot exceed $(3^n - 1)/2$.

9. a.

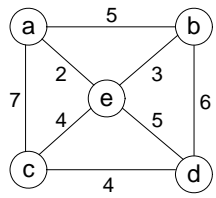

Applying Prim's algorithm to the graph

we obtain

Tree vertices	Priority queue of remaining vertices
a(-,-)	b(a,5) c(a,7) d(a,∞) **e(a,2)**
e(a,2)	**b(e,3)** c(e,4) d(e,5)
b(e,3)	**c(e,4)** d(e,5)
c(e,4)	**d(c,4)**
d(c,4)	

The minimum spanning tree found by the algorithm comprises the edges *ae*, *eb*, *ec*, and *cd*.

b.

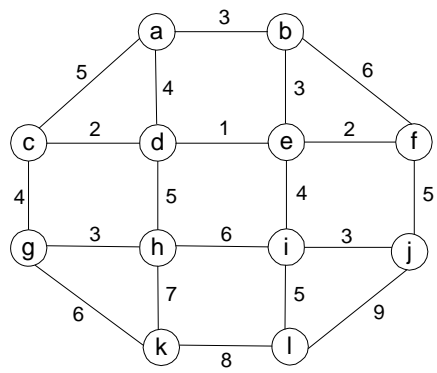

Applying Prim's algorithm to the graph given, we obtain

Tree vertices	Priority queue of fringe vertices
a(-,-)	**b(a,3)** c(a,5) d(a,4)
b(a,3)	c(a,5) d(a,4) **e(b,3)** f(b,6)
e(b,3)	*c(a,5)* **d(e,1)** f(e,2) i(e,4)
d(e,1)	**c(d,2)** f(e,2) i(e,4) h(d,5)
c(d,2)	**f(e,2)** i(e,4) h(d,5) g(c,4)
f(e,2)	**i(e,4)** h(d,5) g(c,4) j(f,5)
i(e,4)	h(d,5) g(c,4) **j(i,3)** l(i,5)
j(i,3)	h(d,5) **g(c,4)** l(i,5)
g(c,4)	**h(g,3)** l(i,5) k(g,6)
h(g,3)	**l(i,5)** k(g,6)
l(i,5)	**k(g,6)**
k(g,6)	

The minimum spanning tree found by the algorithm comprises the edges ab, be, ed, dc, ef, ei, ij, cg, gh, il, gk.

10. There is no need to check the graph's connectivity because Prim's algorithm can do it itself. If the algorithm reaches all the graph's vertices (via edges of finite lengths), the graph is connected, otherwise, it is not.

11. Prim's algorithm does work correctly on graphs with negative edge weights. One can deduce this from the fact that the proof of the algorithm's correctness doesn't preclude negative numbers. One can also reduce a graph with negative weights to one without them by adding a large enough constant C to all the weights on its edges. This operation will increase the weight of all the spanning trees of a graph given by the same amount equal $C(n-1)$, where n is the number of vertices in the graph.

12. The answer is no. In fact, the minimum spanning tree of the new graph can comprise only edges connecting the new vertex to old ones. For example,

let G be a graph of two vertices with the weight on its only edge between them being 2. If an added vertex is connected to each of the vertices in G by edges of weight 1, these two edges will comprise the minimum spanning tree of G_{new}, and hence won't include the edge of G.

13. a. The simplest and most logical solution is to assign all the edge weights to 1.

    b. Applying a depth-first search (or breadth-first search) traversal to get a depth-first search tree (or a breadth-first search tree), is conceptually simpler and for sparse graphs represented by their adjacency lists faster.

14. The number of spanning trees for any weighted connected graph is a positive finite number. (At least one spanning tree exists, e.g., the one obtained by a depth-first search traversal of the graph. And the number of spanning trees must be finite because any such tree comprises a subset of edges of the finite set of edges of the given graph.) Hence, one can always find a spanning tree with the smallest total weight among the finite number of the candidates.

    Let's prove now that the minimum spanning tree is unique if all the weights are distinct. We'll do this by contradiction, i.e., by assuming that there exists a graph $G = (V, E)$ with all distinct weights but with more than one minimum spanning tree. Let $e_1, ..., e_{|V|-1}$ be the list of edges composing the minimum spanning tree T_P obtained by Prim's algorithm with some specific vertex as the algorithm's starting point and let T' be another minimum spanning tree. Let $e_i = (v, u)$ be the first edge in the list $e_1, ..., e_{|V|-1}$ of the edges of T_P which is not in T' (if $T_P \neq T'$, such edge must exist) and let (v, u') be an edge of T' connecting v with a vertex not in the subtree T_{i-1} formed by $\{e_1, ..., e_{i-1}\}$ (if $i = 1$, T_{i-1} consists of vertex v only). Similarly to the proof of Prim's algorithms correctness, let us replace (v, u') by $e_i = (v, u)$ in T'. It will create another spanning tree, whose weight is smaller than the weight of T' because the weight of $e_i = (v, u)$ is smaller than the weight of (v, u'). (Since e_i was chosen by Prim's algorithm, its weight is the smallest among all the weights on the edges connecting the tree vertices of the subtree T_{i-1} and the vertices adjacent to it. And since all the weights are distinct, the weight of (v, u') must be strictly greater than the weight of $e_i = (v, u)$.) This contradicts the assumption that T' was a minimum spanning tree.

15. If a key's value in a min-heap was decreased, it may need to be pushed up (via swaps) along the chain of its ancestors until it is smaller than or equal to its parent or reaches the root. If a key's value in a min-heap was increased, it may need to be pushed down by swaps with the smaller of its current children until it is smaller than or equal to its children or reaches a

leaf. Since the height of a min-heap with n nodes is equal to $\lfloor \log_2 n \rfloor$ (by the same reason the height of a max-heap is given by this formula—see Section 6.4), the operation's efficiency is in $O(\log n)$. (Note: The old value of the key in question need not be known, of course. Comparing the new value with that of the parent and, if the min-heap condition holds, with the smaller of the two children, will suffice.)

Exercises 9.2

1. Apply Kruskal's algorithm to find a minimum spanning tree of the following graphs.

   a.

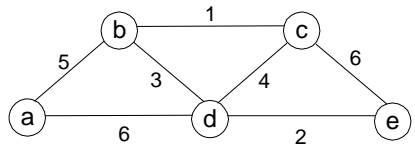

   b.

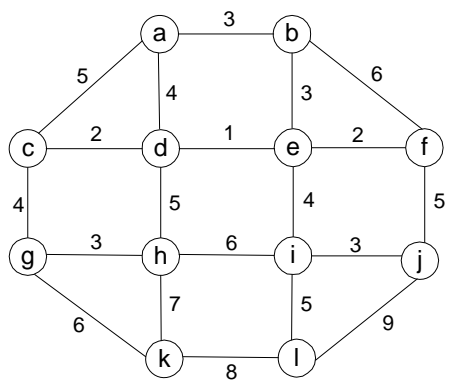

2. Indicate whether the following statements are true or false:

   a. If e is a minimum-weight edge in a connected weighted graph, it must be among edges of at least one minimum spanning tree of the graph.

   b. If e is a minimum-weight edge in a connected weighted graph, it must be among edges of each minimum spanning tree of the graph.

   c. If edge weights of a connected weighted graph are all distinct, the graph must have exactly one minimum spanning tree.

   d. If edge weights of a connected weighted graph are not all distinct, the graph must have more than one minimum spanning tree.

3. What changes, if any, need to be made in algorithm *Kruskal* to make it find a ***minimum spanning forest*** for an arbitrary graph? (A minimum spanning forest is a forest whose trees are minimum spanning trees of the graph's connected components.)

4. Does Kruskal's algorithm work correctly on graphs that have negative edge weights?

5. Design an algorithm for finding a ***maximum spanning tree***—a spanning tree with the largest possible edge weight—of a weighted connected graph.

6. Rewrite pseudocode of Kruskal's algorithm in terms of the operations of the disjoint subsets' ADT.

7. ▷ Prove the correctness of Kruskal's algorithm.

8. Prove that the time efficiency of $find(x)$ is in $O(\log n)$ for the union-by-size version of quick union.

9. Find at least two Web sites with animations of Kruskal's and Prim's algorithms. Discuss their merits and demerits..

10. Design and conduct an experiment to empirically compare the efficiencies of Prim's and Kruskal's algorithms on random graphs of different sizes and densities.

11. ► ***Steiner tree*** Four villages are located at the vertices of a unit square in the Euclidean plane. You are asked to connect them by the shortest network of roads so that there is a path between every pair of the villages along those roads. Find such a network.

Hints to Exercises 9.2

1. Trace the algorithm for the given graphs the same way it is done for another input in the section.

2. Two of the four assertions are true; the other two are false.

3. Applying Kruskal's algorithm to a disconnected graph should help to answer the question.

4. One way to answer the question is to transform a graph with negative weights to one with all positive weights.

5. Is the general trick of transforming maximization problems to their minimization counterparts (see Section 6.6) applicable here?

6. Substitute the three operations of the disjoint subsets' ADT—$makeset(x)$, $find(x)$, and $union(x, y)$—in the appropriate places of the algorithm's pseudocode given in the section.

7. Follow the plan used in Section 9.1 to prove the correctness of Prim's algorithm.

8. The argument is very similar to the one made in the section for the union-by-size version of quick find.

9. n/a

10. n/a

11. The question is not trivial, because introducing extra points (called *Steiner points*) may make the total length of the network smaller than that of a minimum spanning tree of the square. Solving first the problem for three equidistant points might give you an indication of what a solution to the problem in question could look like.

Solutions to Exercises 9.2

1. a.

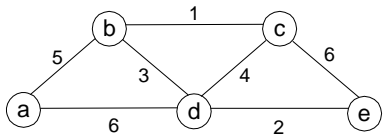

Tree edges	Sorted list of edges (selected edges are shown in bold)							Illustration
	bc 1	de 2	bd 3	cd 4	ab 5	ad 6	ce 6	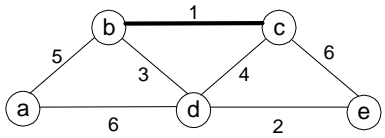
bc 1	bc 1	**de** 2	bd 3	cd 4	ab 5	ad 6	ce 6	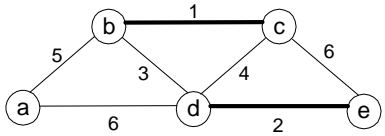
de 2	bc 1	de 2	**bd** 3	cd 4	ab 5	ad 6	ce 6	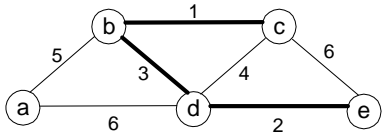
bd 3	bc 1	de 2	bd 3	cd 4	**ab** 5	ad 6	ce 6	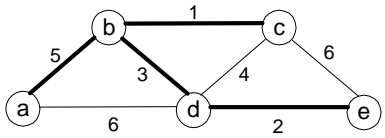
ab 5								

b.

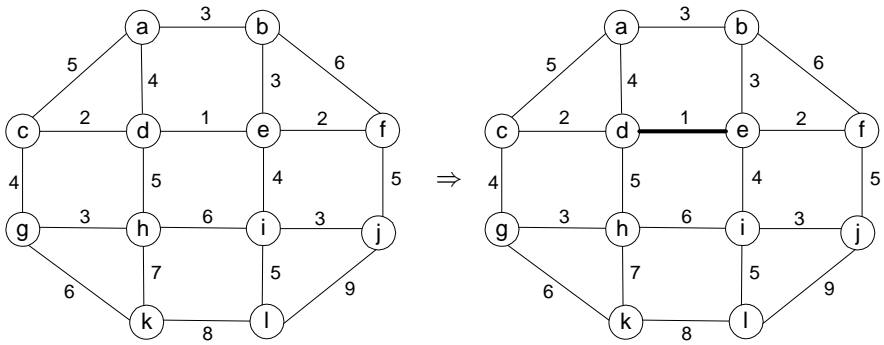

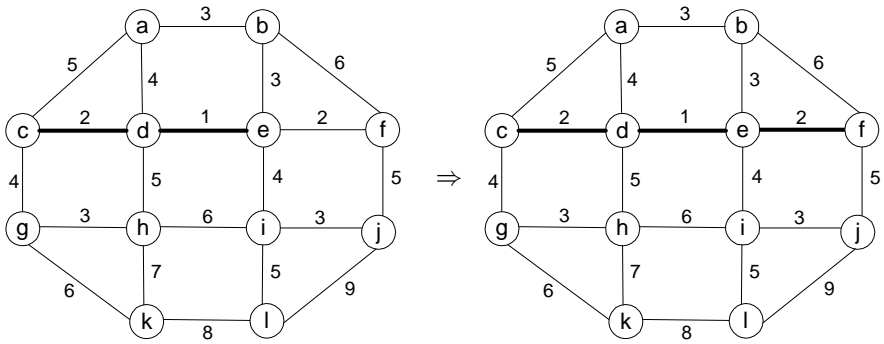

a b c d e f g h i j k l
3 5 6 4 3 2 1 2 4 5 4 5 3 6 3 7 5 9 6 8
⇒
a b c d e f g h i j k l
3 5 6 4 3 2 1 2 4 5 4 5 3 6 3 7 5 9 6 8

⇒

a b c d e f g h i j k l
3 5 6 4 3 2 1 2 4 5 4 5 3 6 3 7 5 9 6 8
⇒
a b c d e f g h i j k l
3 5 6 4 3 2 1 2 4 5 4 5 3 6 3 7 5 9 6 8

⇒

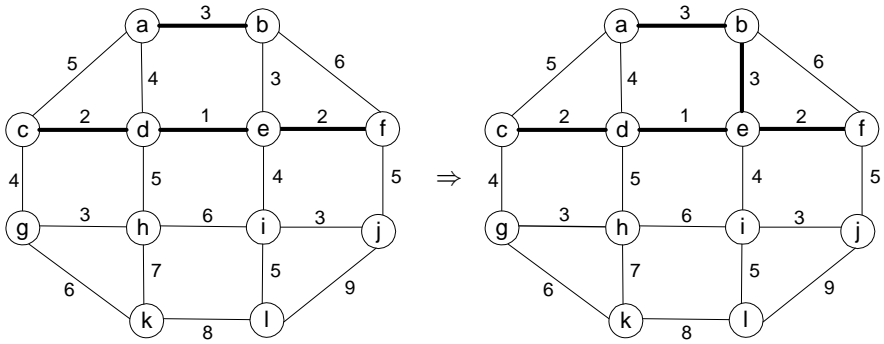
a b c d e f g h i j k l
3 5 6 4 3 2 1 2 4 5 4 5 3 6 3 7 5 9 6 8
⇒
a b c d e f g h i j k l
3 5 6 4 3 2 1 2 4 5 4 5 3 6 3 7 5 9 6 8

⇒

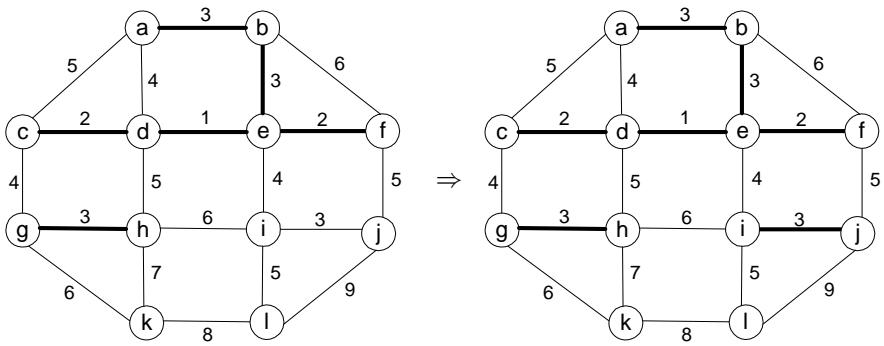

⇒

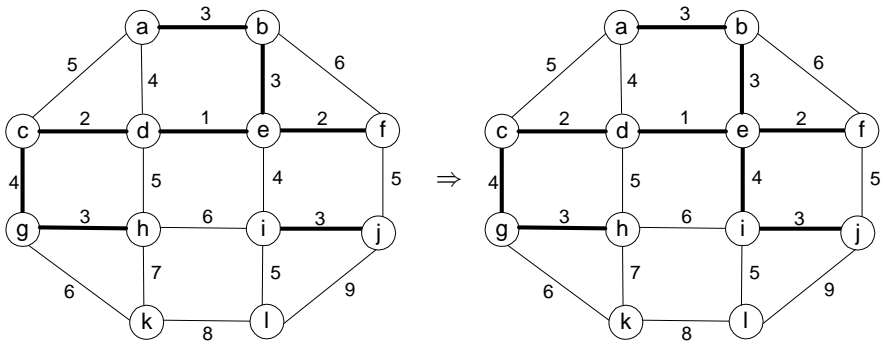

⇒

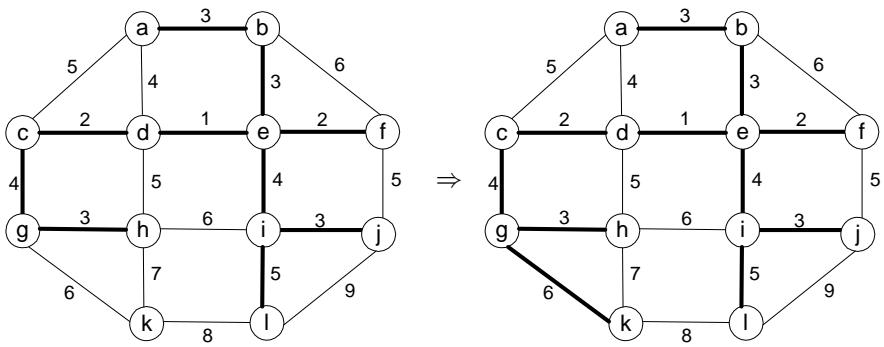

2. a. True. (Otherwise, Kruskal's algorithm would be invalid.)

   b. False. As a simple counterexample, consider a complete graph with three vertices and the same weight on its three edges

   c. True (Problem 14 in Exercises 9.1).

d. False (see, for example, the graph of Problem 1a).

3. Since the number of edges in a minimum spanning forest of a graph with $|V|$ vertices and $|C|$ connected components is equal to $|V| - |C|$ (this formula is a simple generalization of $|E| = |V| - 1$ for connected graphs), *Kruskal*(G) will never get to $|V| - 1$ tree edges unless the graph is connected. A simple remedy is to replace the loop **while** *ecounter* $< |V| - 1$ with **while** $k < |E|$ to make the algorithm stop after exhausting the sorted list of its edges.

4. Both algorithms work correctly for graphs with negative edge weights. One way of showing this is to add to all the weights of a graph with negative weights some large positive number. This makes all the new weights positive, and one can "translate" the algorithms' actions on the new graph to the corresponding actions on the old one. Alternatively, you can check that the proofs justifying the algorithms' correctness do not depend on the edge weights being nonnegative.

5. Replace each weight $w(u, v)$ by $-w(u, v)$ and apply any minimum spanning tree algorithm that works on graphs with arbitrary weights (e.g., Prim's or Kruskal's algorithm) to the graph with the new weights.

6. **Algorithm** *Kruskal*(G)
   //Kruskal's algorithm with explicit disjoint-subsets operations
   //Input: A weighted connected graph $G = \langle V, E \rangle$
   //Output: E_T, the set of edges composing a minimum spanning tree of G
   sort E in nondecreasing order of the edge weights $w(e_{i_1}) \leq ... \leq w(e_{i_{|E|}})$
   for each vertex $v \in V$ *make*(v)
   $E_T \leftarrow \emptyset$; *ecounter* $\leftarrow 0$ //initialize the set of tree edges and its size
   $k \leftarrow 0$ //the number of processed edges
   while *ecounter* $< |V| - 1$
   $\quad k \leftarrow k + 1$
   $\quad$ **if** *find*$(u) \neq$ *find*(v) //u, v are the endpoints of edge e_{i_k}
   $\quad\quad E_T \leftarrow E_T \cup \{e_{i_k}\}$; *ecounter* $\leftarrow$ *ecounter* $+ 1$
   $\quad\quad$ *union*(u, v)
   return E_T

7.

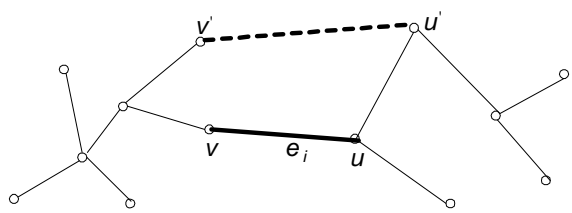

Let us prove by induction that each of the forests F_i, $i = 0, ..., |V| - 1$, of Kruskal's algorithm is a part (i.e., a subgraph) of some minimum spanning tree. (This immediately implies, of course, that the last forest in the sequence, $F_{|V|-1}$, is a minimum spanning tree itself. Indeed, it contains all vertices of the graph, and it is connected because it is both acyclic and has $|V| - 1$ edges.) The basis of the induction is trivial, since F_0 is

made up of $|V|$ single-vertex trees and therefore must be a subgraph of any spanning tree of the graph. For the inductive step, let us assume that F_{i-1} is a subgraph of some minimum spanning tree T. We need to prove that F_i, generated from F_{i-1} by Kruskal's algorithm, is also a part of a minimum spanning tree. We prove this by contradiction by assuming that no minimum spanning tree of the graph can contain F_i. Let $e_i = (v, u)$ be the minimum weight edge added by Kruskal's algorithm to forest F_{i-1} to obtain forest F_i. (Note that vertices v and u must belong to different trees of F_{i-1}—otherwise, edge (v, u) would've created a cycle.) By our assumption, e_i cannot belong to T. Therefore, if we add e_i to T, a cycle must be formed (see the figure below). In addition to edge $e_i = (v, u)$, this cycle must contain another edge (v', u') connecting a vertex v' in the same tree of F_{i-1} as v to a vertex u' not in that tree. (It is possible that v' coincides with v or u' coincides with u but not both.) If we now delete the edge (v', u') from this cycle, we will obtain another spanning tree of the entire graph whose weight is less than or equal to the weight of T since the weight of e_i is less than or equal to the weight of (v', u'). Hence, this spanning tree is a minimum spanning tree, which contradicts the assumption that no minimum spanning tree contains F_i. This completes the correctness proof of Kruskal's algorithm.

8. In the *union-by-size* version of *quick-union*, each vertex starts at depth 0 of its own tree. The depth of a vertex increases by 1 when the tree it is in is attached to a tree with at least as many nodes during a union operation. Since the total number of nodes in the new tree containing the node is at least twice as much as in the old one, the number of such increases cannot exceed $\log_2 n$. Therefore the height of any tree (which is the largest depth of the tree's nodes) generated by a legitimate sequence of unions will not exceed $\log_2 n$. Hence, the efficiency of *find*(x) is in $O(\log n)$ because *find*(x) traverses the pointer chain from the x's node to the tree's root.

9. n/a

10. n/a

11.

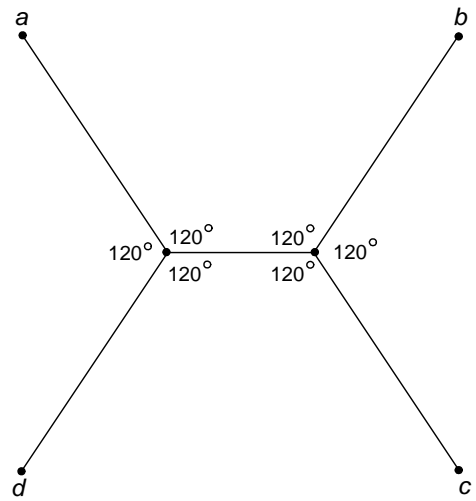

The minimum Steiner tree that solves the problem is shown below. (The other solution can be obtained by rotating the figure 90°.)

Note: A popular discussion of Steiner trees can be found in "Last Recreations: Hydras, Eggs, and Other Mathematical Mystifications" by Martin Gardner. In general, no polynomial time algorithm is known for finding a minimum Steiner tree; moreover, the problem is known to be *NP*-hard (see Section 11.3). For the state-of-the-art information, see, e.g., The Steiner Tree Page at http://ganley.org/steiner/.

12. n/a

Exercises 9.3

1. Explain what adjustments if any need to be made in Dijkstra's algorithm and/or in an underlying graph to solve the following problems.

   a. Solve the single-source shortest-paths problem for directed weighted graphs.

   b. Find a shortest path between two given vertices of a weighted graph or digraph. (This variation is called the ***single-pair shortest-path problem***.)

   c. Find the shortest paths to a given vertex from each other vertex of a weighted graph or digraph. (This variation is called the ***single-destination shortest-paths problem***.)

   d. Solve the single-source shortest-path problem in a graph with nonnegative numbers assigned to its vertices (and the length of a path defined as the sum of the vertex numbers on the path).

2. Solve the following instances of the single-source shortest-paths problem with vertex a as the source:

   a.

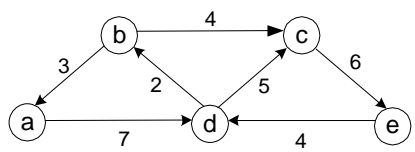

   b.

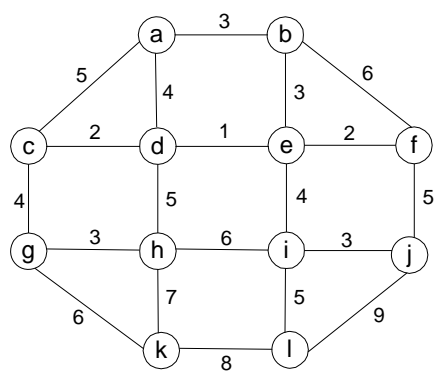

3. Give a counterexample that shows that Dijkstra's algorithm may not work for a weighted connected graph with negative weights.

4. Let T be a tree constructed by Dijkstra's algorithm in the process of solving the single-source shortest-path problem for a weighted connected graph G.

   a. True or false: T is a spanning tree of G?

   b. True or false: T is a minimum spanning tree of G?

5. Write pseudocode for a simpler version of Dijkstra's algorithm that finds only the distances (i.e., the lengths of shortest paths but not shortest paths themselves) from a given vertex to all other vertices of a graph represented by its weight matrix.

6. $\triangleright$ Prove the correctness of Dijkstra's algorithm for graphs with positive weights.

7. Design a linear-time algorithm for solving the single-source shortest-paths problem for dags (directed acyclic graphs) represented by their adjacency lists.

8. Explain how the minimum-sum descent problem (Problem 8 in Exercises 8.1) can be solved by Dijkstra's algorithm.

9. *Shortest-path modeling* Assume you have a model of a weighted connected graph made of balls (representing the vertices) connected by strings of appropriate lengths (representing the edges).

   a. Describe how you can solve the single-pair shortest-path problem with this model.

   b. Describe how you can solve the single-source shortest-paths problem with this model.

10. Revisit Problem 6 in Exercises 1.3 about determining the best route for a subway passenger to take from one designated station to another in a well-developed subway system like those in Washington, DC, and London, UK. Write a program for this task.

Hints to Exercises 9.3

1. One of the questions requires no changes in either the algorithm or the graph; the others require simple adjustments.

2. Just trace the algorithm on the given graphs the same way it is done for an example in the section.

3. Your counterexample can be a graph with just three vertices.

4. Only one of the assertions is correct. Find a small counterexample for the other.

5. Simplify the pseudocode given in the section by implementing the priority queue as an unordered array and ignoring the parental labeling of vertices.

6. Prove it by induction on the number of vertices included in the tree constructed by the algorithm.

7. Topologically sort the dag's vertices first.

8. To get a graph, connect numbers on adjacent levels that can be components of a sum from the apex to the base. Then figure out how to deal with the fact that the weights are assigned to vertices rather than edges.

9. Take advantage of the ways of thinking used in geometry and physics.

10. Before you embark on implementing a shortest-path algorithm, you have to decide what criterion determines the "best route". Of course, it would be highly desirable to have a program asking the user which of several possible criteria he or she wants applied.

Solutions to Exercises 9.3

1. a. It will suffice to take into account edge directions in processing adjacent vertices.

   b. Start the algorithm at one of the given vertices and stop it as soon as the other vertex is added to the tree.

   c. If the given graph is undirected, solve the single-source problem with the destination vertex as the source and reverse all the paths obtained in the solution. If the given graph is directed, reverse all its edges first, solve the single-source problem for the new digraph with the destination vertex as the source, and reverse the direction of all the paths obtained in the solution.

   d. Create a new graph by replacing every vertex v with two vertices v' and v'' connected by an edge whose weight is equal to the given weight of vertex v. All the edges entering and leaving v in the original graph will enter v' and leave v'' in the new graph, respectively. Assign the weight of 0 to each original edge. Applying Dijkstra's algorithm to the new graph will solve the problem.

2. a.

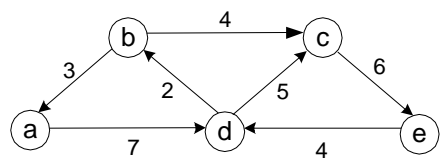

Tree vertices	Remaining vertices
a(-,0)	b(-,∞) c(–,∞) **d(a,**7) e(-,∞)
d(a,7)	**b(d,7+2)** c(d,7+5) e(-,∞)
b(d,9)	**c(d,12)** e(-,∞)
c(d,12)	**e(c,12+6)**
e(c,18)	

The shortest paths (identified by following nonnumeric labels backwards from a destination vertex to the source) and their lengths are:

from a to d:	$a-d$	of length 7
from a to b:	$a-d-b$	of length 9
from a to c:	$a-d-c$	of length 12
from a to e:	$a-d-c-e$	of length 18

b.

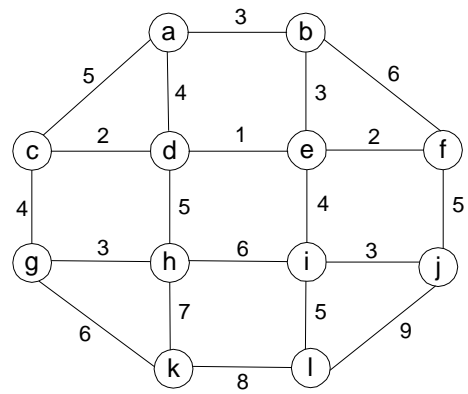

Tree vertices	Fringe vertices	Shortest paths from a
a(-,0)	**b(a,3)** c(a,5) d(a,4)	to b: $a-b$ of length 3
b(a,3)	c(a,5) **d(a,4)** e(b,3+3) f(b,3+6)	to d: $a-d$ of length 4
d(a,4)	**c(a,5)** e(d,4+1) f(a,9) h(d,4+5)	to c: $a-c$ of length 5
c(a,5)	**e(d,5)** f(a,9) h(d,9) g(c,5+4))	to e: $a-d-e$ of length 5
e(d,5)	**f(e,5+2)** h(d,9) g(c,9) i(e,5+4)	to f: $a-d-e-f$ of length 7
f(e,7)	**h(d,9)** g(c,9) i(e,9) j(f,7+5)	to h: $a-d-h$ of length 9
h(d,9)	**g(c,9)** i(e,9) j(f,12) k(h,9+7))	to g: $a-c-g$ of length 9
g(c,9)	**i(e,9)** j(f,12) k(g,9+6)	to i: $a-d-e-i$ of length 9
i(e,9)	**j(f,12)** k(g,15) l(i,9+5)	to j: $a-d-e-f-j$ of length 12
j(f,12)	k(g,15) **l(i,14)**	to l: $a-d-e-i-l$ of length 14
l(i,14)	**k(g,15)**	to k: $a-c-g-k$ of length 15
k(g,15)		

3.

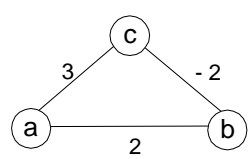

Consider, for example, the graph

As the shortest path from a to b, Dijkstra's algorithm yields $a-b$ of length 2, which is longer than $a-c-b$ of length 1.

4. a. True: On each iteration, we add to a previously constructed tree an edge connecting a vertex in the tree to a vertex that is not in the tree. So, the resulting structure must be a tree. And, after the last operation,

it includes all the vertices of the graph. Hence, it's a spanning tree.

b.

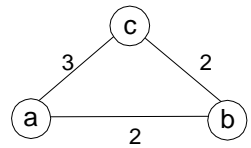

False. Here is a simple counterexample:

With vertex a as the source, Dijkstra's algorithm yields, as the shortest path tree, the tree composed of edges (a, b) and (a, c). The graph's minimum spanning tree is composed of (a, b) and (b, c).

5. **Algorithm** *SimpleDijkstra*$(W[0..n-1, 0..n-1], s)$
//Input: A matrix of nonnegative edge weights W and
// integer s between 0 and $n-1$ indicating the source
//Output: An array $D[0..n-1]$ of the shortest path lengths
// from s to all vertices
for $i \leftarrow 0$ **to** $n-1$ **do**
  $D[i] \leftarrow \infty$; $treeflag[i] \leftarrow$ **false**
$D[s] \leftarrow 0$
for $i \leftarrow 0$ **to** $n-1$ **do**
  $dmin \leftarrow \infty$
  for $j \leftarrow 0$ **to** $n-1$ **do**
    if not $treeflag[j]$ **and** $D[j] < dmin$
      $jmin \leftarrow j$; $dmin \leftarrow D[jmin]$
  $treeflag[jmin] \leftarrow$ **true**
  for $j \leftarrow 0$ **to** $n-1$ **do**
    if not $treeflag[j]$ **and** $dmin + W[jmin, j] < \infty$
      $D[j] \leftarrow dmin + W[jmin, j]$
return D

6. We will prove by induction on the number of vertices i in tree T_i constructed by Dijkstra's algorithm that this tree contains i closest vertices to source s (including the source itself), for each of which the tree path from s to v is a shortest path of length d_v. For $i = 1$, the assertion is obviously true for the trivial path from the source to itself. For the general step, assume that it is true for the algorithm's tree T_i with i vertices. Let v_{i+1} be the vertex added next to the tree by the algorithm. All the vertices on a shortest path from s to v_{i+1} preceding v_{i+1} must be in T_i because they are closer to s than v_{i+1}. (Otherwise, the first vertex on the path from s to v_{i+1} that is not in T_i would've been added to T_i instead of v_{i+1}.) Hence, the $(i+1)$st closest vertex can be selected as the algorithm does: by minimizing the sum of d_v (the shortest distance from s to $v \in T_i$

by the assumption of the induction) and the length of the edge from v to an adjacent vertex not in the tree.

7. **Algorithm** *DagShortestPaths*(G, s)
   //Solves the single-source shortest paths problem for a dag
   //Input: A weighted dag $G = \langle V, E \rangle$ and its vertex s
   //Output: The length d_v of a shortest path from s to v and
   // its penultimate vertex p_v for every vertex v in V
   topologically sort the vertices of G
   for every vertex v **do**
   $d_v \leftarrow \infty$; $p_v \leftarrow$ **null**
   $d_s \leftarrow 0$
   for every vertex v taken in topological order **do**
   for every vertex u adjacent to v **do**
   if $d_v + w(v, u) < d_u$
   $d_u \leftarrow d_v + w(v, u)$; $p_u \leftarrow v$

   Topological sorting can be done in $\Theta(|V|+|E|)$ time (see Section 4.2). The distance initialization takes $\Theta(|V|)$ time. The innermost loop is executed for every edge of the dag. Hence, the total running time is in $\Theta(|V|+|E|)$.

8. Create a digraph by connecting numbers on adjacent levels of the triangle that can be components of a sum from the apex to the base. As a weight of an edge connecting two numbers, assign the lower of the two (i.e., the one closer to the base). Apply Dijkstra's algorithm with the source at the apex of the triangle. Stop the algorithm as soon as the shortest path to a number/vertex at the triangle's base is reached. Note that the length of the shortest path is smaller than the minimum sum from the apex to the base by the number at the apex.

9. a. Take the two balls representing the two singled out vertices in two hands and stretch the model to get the shortest path in question as a straight line between the two ball-vertices.

   b. Hold the ball representing the source in one hand and let the rest of the model hang down: The force of gravity will make the shortest path to each of the other balls be on a straight line down.

10. n/a

Exercises 9.4

1. a. Construct a Huffman code for the following data:

character	A	B	C	D	_
probability	0.4	0.1	0.2	0.15	0.15

   b. Encode the text `ABACABAD` using the code of question a.

   c. Decode the text whose encoding is 100010111001010 in the code of question a.

2. For data transmission purposes, it is often desirable to have a code with a minimum variance of the codeword lengths (among codes of the same average length). Compute the average and variance of the codeword length in two Huffman codes that result from a different tie breaking during a Huffman code construction for the following data:

character	A	B	C	D	E
probability	0.1	0.1	0.2	0.2	0.4

   Indicate whether each of the following properties are true for every Huffman code.

   a. The codewords of the two least frequent characters have the same length.

   b. The codeword's length of a more frequent character is always smaller than or equal to the codeword's length of a less frequent one.

3. What is the maximal length of a codeword possible in a Huffman encoding of an alphabet of n characters?

4. a. Write pseudocode of the Huffman tree construction algorithm.

   b. What is the time efficiency class of the algorithm for constructing a Huffman tree as a function of the alphabet's size?

5. Show that a Huffman tree can be constructed in linear time if the alphabet's characters are given in a sorted order of their frequencies.

6. Given a Huffman coding tree, which algorithm would you use to get the codewords for all the characters? What is its time-efficiency class as a function of the alphabet's size?

7. Explain how one can generate a Huffman code without an explicit generation of a Huffman coding tree.

8. a. Write a program that constructs a Huffman code for a given English text and encode it.

   b. Write a program for decoding an English text which has been encoded with a Huffman code.

   c. Experiment with your encoding program to find a range of typical compression ratios for Huffman's encoding of English texts of, say, 1000 words.

   d. Experiment with your encoding program to find out how sensitive the compression ratios are to using standard estimates of frequencies instead of actual frequencies of character occurrences in English texts.

9. *Card guessing* Design a strategy that minimizes the expected number of questions asked in the following game [Gar94]. You have a deck of cards that consists of one ace of spades, two deuces of spades, three threes, and on up to nine nines, making 45 cards in all. Someone draws a card from the shuffled deck, which you have to identify by asking questions answerable with yes or no.

Hints to Exercises 9.4

1. See the example given in the section.

2. After combining the two nodes with the lowest probabilities, resolve the tie arising on the next iteration in two different ways. For each of the two Huffman codes obtained, compute the mean and variance of the codeword length.

3. You may base your answers on the way Huffman's algorithm works or on the fact that Huffman codes are known to be optimal prefix codes.

4. The maximal length of a codeword relates to the height of Huffman's coding tree in an obvious fashion. Try to find a set of n specific frequencies for an alphabet of size n for which the tree has the shape yielding the longest codeword possible.

5. a. What is the most appropriate data structure for an algorithm whose principal operation is finding the two smallest elements in a given set, deleting them, and then adding a new item to the remaining ones?

   b. Identify the principal operations of the algorithm, the number of times they are executed, and their efficiencies for the data structure used.

6. Maintain two queues: one for given frequencies, the other for weights of new trees.

7. It would be natural to use one of the standard traversal algorithms.

8. Generate the codewords right to left.

9. n/a

10. A similar example was discussed at the end of Section 9.4. Construct Huffman's tree and then come up with specific questions that would yield that tree. (You are allowed to ask questions such as: Is this card the ace, or a seven, or an eight?)

Solutions to Exercises 9.4

1. a.

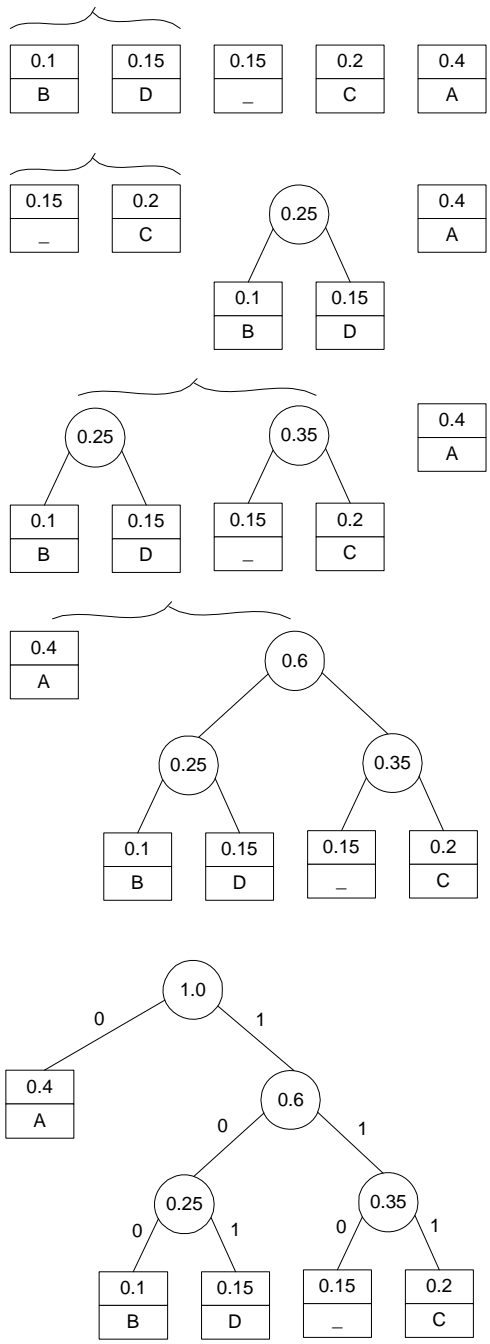

character	A	B	C	D	_
probability	0.4	0.1	0.2	0.15	0.15
codeword	0	100	111	101	110

b. The text `ABACABAD` will be encoded as 0100011101000101.

c. With the code of part a, 100010111001010 will be decoded as

$$\underset{B}{100}|\underset{A}{0}|\underset{D}{101}|\underset{\_}{110}|\underset{A}{0}|\underset{D}{101}|\underset{A}{0}$$

2.

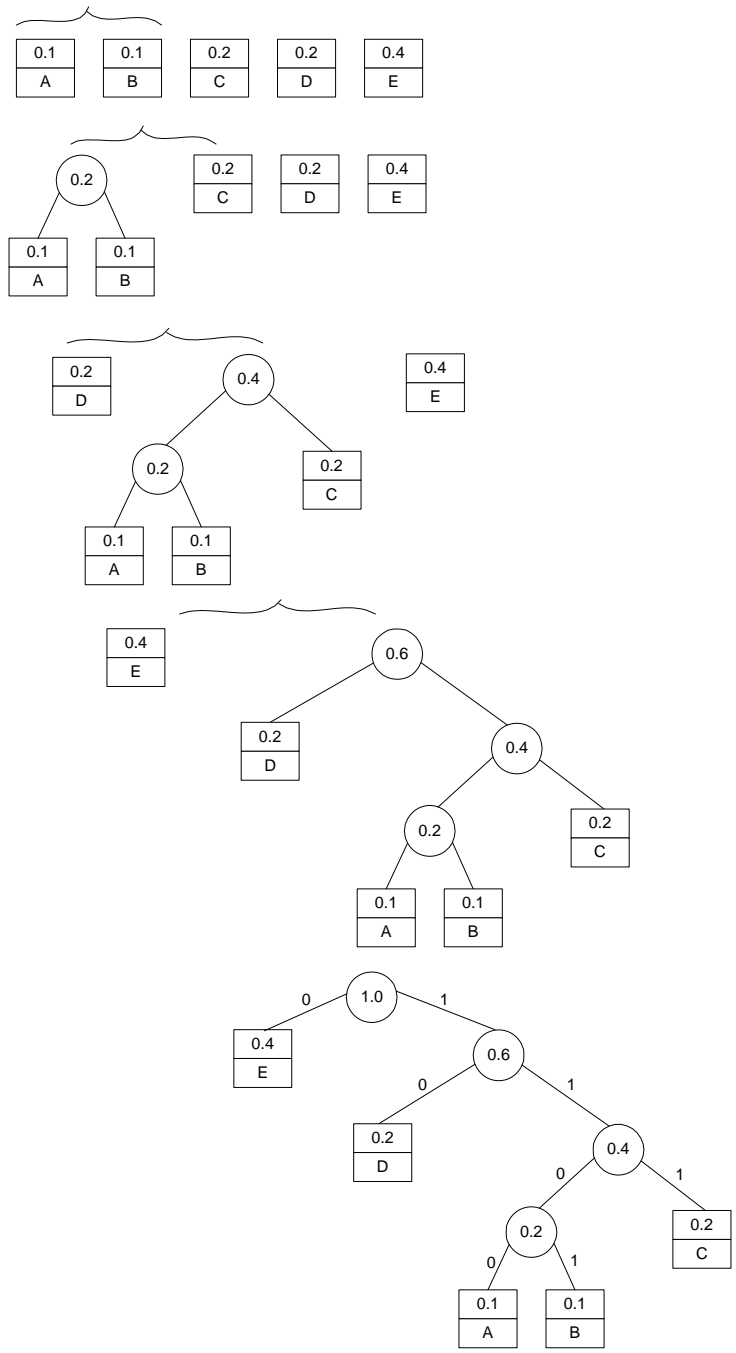

Here is one way:

character	A	B	C	D	E
probability	0.1	0.1	0.2	0.2	0.4
codeword	1100	1101	111	10	0
length	4	4	3	2	1

Thus, the mean and variance of the codeword's length are, respectively,

$$\begin{aligned}
\bar{l} &= \sum_{i=1}^{5} l_i p_i = 4 \cdot 0.1 + 4 \cdot 0.1 + 3 \cdot 0.2 + 2 \cdot 0.2 + 1 \cdot 0.4 = 2.2 \quad \text{and} \\
Var &= \sum_{i=1}^{5} (l_i - \bar{l})^2 p_i = (4\text{-}2.2)^2 0.1 + (4\text{-}2.2)^2 0.1 + (3\text{-}2.2)^2 0.2 + (2\text{-}2.2)^2 0.2 + (1\text{-}2.2)^2 0.4 = 1.36.
\end{aligned}$$

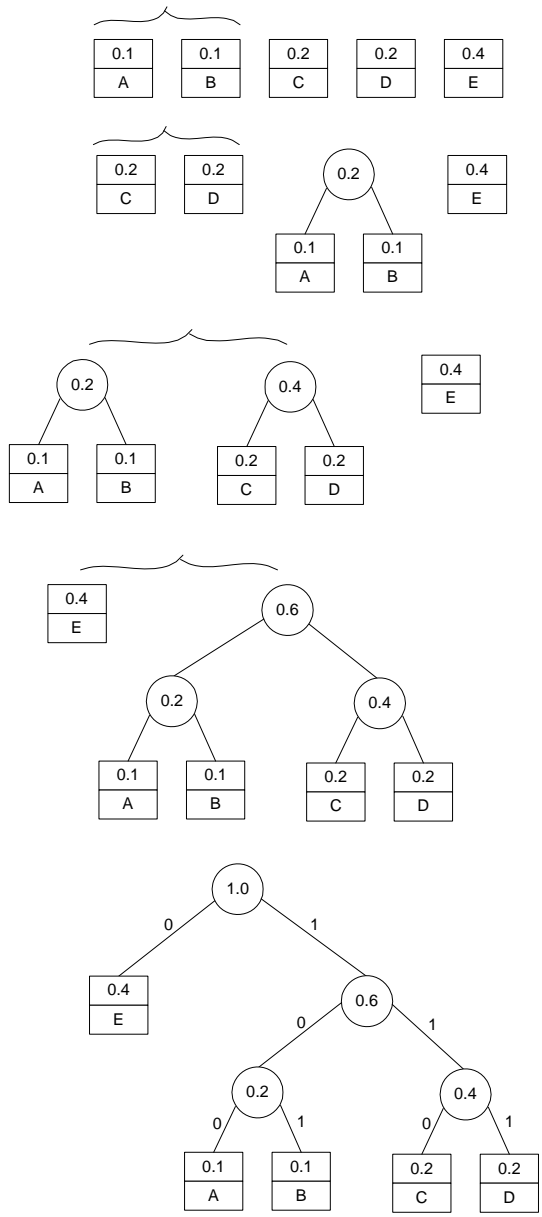

Here is another way:

character	A	B	C	D	E
probability	0.1	0.1	0.2	0.2	0.4
codeword	100	101	110	111	0
length	3	3	3	3	1

Thus, the mean and variance of the codeword's length are, respectively,

$$\bar{l} = \sum_{i=1}^{5} l_i p_i = 2.2 \quad \text{and} \quad Var = \sum_{i=1}^{5} (l_i - \bar{l})^2 p_i = 0.96.$$

3. a. Yes. This follows immediately from the way Huffman's algorithm operates: after each of its iterations, the two least frequent characters that are combined on the first iteration are always on the same level of their tree in the algorithm's forest. An easy formal proof of this obvious observation is by induction.
(Note that if there are more than two least frequent characters, the assertion may be false for some pair of them, e.g., $A(\frac{1}{3})$, $B(\frac{1}{3})$, $C(\frac{1}{3})$.)

   b. Yes. Let's use the optimality of Huffman codes to prove this property by contradiction. Assume that there exists a Huffman code containing two characters c_i and c_j such that $p(c_i) > p(c_j)$ and $l(w(c_i)) > l(w(c_j))$, where $p(c_i)$ and $l(w(c_i))$ are the probability and codeword's length of c_i, respectively, and $p(c_j)$ and $l(w(c_j))$ are the probability and codeword's length of c_j, respectively. Let's create a new code by simply swapping the codewords of c_1 and c_2 and leaving the codewords for all the other characters the same. The new code will obviously remain prefix-free and its expected length $\sum_{k=1}^{n} l(w(c_k))p(c_k))$ will be smaller than that of the initial code. This contradicts the optimality of the initial Huffman code and, hence, proves the property in question.

4. The answer is $n-1$. Since two leaves corresponding to the two least frequent characters must be on the same level of the tree, the tallest Huffman coding tree has to have the remaining leaves each on its own level. The height of such a tree is $n-1$. An easy and natural way to get a Huffman tree of this shape is by assuming that $p_1 \leq p_2 < ... < p_n$ and having the weight W_i of a tree created on the ith iteration of Huffman's algorithm, $i = 1, 2, ..., n-2$, be less than or equal to p_{i+2}. (Note that for such inputs, $W_i = \sum_{k=1}^{i+1} p_k$ for every $i = 1, 2, ..., n-1$.)

   As a specific example, it's convenient to consider consecutive powers of 2:

$$p_1 = p_2 \quad \text{and} \quad p_i = 2^{i-n-1} \text{ for } i = 2, ..., n.$$

   (For, say, $n = 4$, we have $p_1 = p_2 = 1/8$, $p_3 = 1/4$ and $p_4 = 1/2$.) Indeed, $p_i = 2^i/2^{n+1}$ is an increasing sequence as a function of i. Further,

$W_i = p_{i+2}$ for every $i = 1, 2, ..., n-2$, since

$$\begin{aligned} W_i &= \sum_{k=1}^{i+1} p_k = p_1 + \sum_{k=2}^{i+1} p_k = 2^2/2^{n+1} + \sum_{k=2}^{i+1} 2^k/2^{n+1} = \frac{1}{2^{n+1}}(2^2 + \sum_{k=2}^{i+1} 2^k) \\ &= \frac{1}{2^{n+1}}(2^2 + (2^{i+2} - 4)) = \frac{2^{i+2}}{2^{n+1}} = p_{i+2}. \end{aligned}$$

5. a. The following pseudocode is based on maintaining a priority queue of trees, with the priorities equal the trees' weights.

Algorithm *Huffman*$(W[0..n-1])$
//Constructs Huffman's tree
//Input: An array $W[0..n-1]$ of weights
//Output: A Huffman tree with the given weights assigned to its leaves
initialize priority queue Q of size n with one-node trees and priorities equal to the elements of $W[0..n-1]$
while Q has more than one element **do**
    $T_l \leftarrow$ the minimum-weight tree in Q
    delete the minimum-weight tree in Q
    $T_r \leftarrow$ the minimum-weight tree in Q
    delete the minimum-weight tree in Q
    create a new tree T with T_l and T_r as its left and right subtrees
        and the weight equal to the sum of T_l and T_r weights
    insert T into Q
return T

Note: See also Problem 6 for an alternative algorithm.

b. The algorithm requires the following operations: initializing a priority queue, deleting its smallest element $2(n-1)$ times, computing the weight of a combined tree and inserting it into the priority queue $n-1$ times. The overall running time will be dominated by the time spent on deletions, even taking into account that the size of the priority queue will be decreasing from n to 2. For the min-heap implementation, the time efficiency will be in $O(n \log n)$; for the array or linked list representations, it will be in $O(n^2)$. (Note: For the coding application of Huffman trees, the size of the underlying alphabet is typically not large; hence, a simpler data structure for the priority queue might well suffice.)

6. The critical insight here is that the weights of the trees generated by Huffman's algorithm for nonnegative weights (frequencies) form a nondecreasing sequence. As the hint to this problem suggests, we can then maintain two queues: one for given frequencies in nondecreasing order, the other

for weights of new trees. On each iteration, we do the following: find the two smallest elements among the first two (ordered) elements in the queues (the second queue is empty on the first iteration and can contain just one element thereafter); add their sum to the second queue; and then delete these two elements from their queues. The algorithm stops after $n-1$ iterations (where n is the alphabet's size), each of which requiring a constant time.

7. Use one of the standard traversals of the binary tree and generate a bit string for each node of the tree as follows:. Starting with the empty bit string for the root, append 0 to the node's string when visiting the node's left subtree begins and append 1 to the node's string when visiting the node's right subtree begins. At a leaf, print out the current bit string as the leaf's codeword. Since Huffman's tree with n leaves has a total of $2n-1$ nodes (see Sec. 4.4), the efficiency will be in $\Theta(n)$.

8. We can generate the codewords right to left by the following method that stems immediately from Huffman's algorithm: when two trees are combined, append 0 in front of the current bit strings for each leaf in the left subtree and append 1 in front of the current bit strings for each leaf in the right subtree. (The substrings associated with the initial one-node trees are assumed to be empty.)

9. n/a

10. The probabilities of a selected card be of a particular type is given in the following table:

card	ace	deuce	three	four	five	six	seven	eight	nine
probability	1/45	2/45	3/45	4/45	5/45	6/45	7/45	8/45	9/45

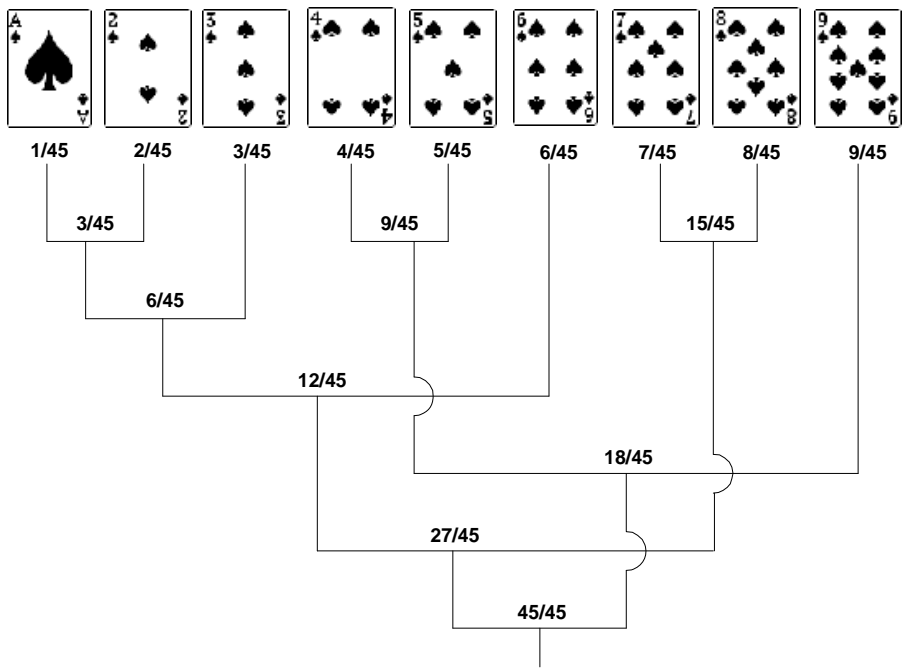

Huffman's tree for this data looks as follows:

The first question this tree implies can be phrased as follows: "Is the selected card a four, a five, or a nine?" . (The other questions can be phrased in a similar fashion.)

The expected number of questions needed to identify a card is equal to the weighted path length from the root to the leaves in the tree:

$$\bar{l} = \sum_{i=1}^{9} l_i p_i = \frac{5 \cdot 1}{45} + \frac{5 \cdot 2}{45} + \frac{4 \cdot 3}{45} + \frac{3 \cdot 5}{45} + \frac{3 \cdot 6}{45} + \frac{3 \cdot 7}{45} + \frac{3 \cdot 8}{45} + \frac{2 \cdot 9}{45} = \frac{135}{45} = 3.$$

This file contains the exercises, hints, and solutions for Chapter 10 of the book "Introduction to the Design and Analysis of Algorithms," 3rd edition, by A. Levitin. The problems that might be challenging for at least some students are marked by $\triangleright$; those that might be difficult for a majority of students are marked by $\blacktriangleright$.

Exercises 10.1

1. Consider the following version of the post office location problem: (Problem 3 in Exercises 3.3): Given n integers x_1, x_2, ..., x_n representing coordinates of n villages located along a straight road, find a location for a post office that minimizes the average distance between the villages. The post office may be, but is not required to be, located at one of the villages. Devise an interative-improvement algorithm for this problem. Is this an efficient way to solve this problem?

2. Solve the following linear programming problems geometrically.

   (a)
   $$\begin{array}{rl} \text{maximize} & 3x + y \\ \text{subject to} & -x + y \leq 1 \\ & 2x + y \leq 4 \\ & x \geq 0, \;\; y \geq 0 \end{array}$$

   (b)
   $$\begin{array}{rl} \text{maximize} & x + 2y \\ \text{subject to} & 4x \geq y \\ & y \leq 3 + x \\ & x \geq 0, \;\; y \geq 0 \end{array}$$

3. Consider the linear programming problem
   $$\begin{array}{rl} \text{minimize} & c_1 x + c_2 y \\ \text{subject to} & x + y \geq 4 \\ & x + 3y \geq 6 \\ & x \geq 0, \;\; y \geq 0 \end{array}$$
   where c_1 and c_2 are some real numbers not both equal to zero.

   (a) Give an example of the coefficient values c_1 and c_2 for which the problem has a unique optimal solution.

   (b) Give an example of the coefficient values c_1 and c_2 for which the problem has infinitely many optimal solutions.

   (c) Give an example of the coefficient values c_1 and c_2 for which the problem does not have an optimal solution.

4. Would the solution to problem (10.2) be different if its inequality constraints were strict, i.e., $x + y < 4$ and $x + 3y < 6$, respectively?

5. Trace the simplex method on

   (a) the problem of Exercise 2a.

   (b) the problem of Exercise 2b.

6. Trace the simplex method on the problem of Example 1 in Section 6.6

   (a) $\triangleright$ by hand.

   (b) by using one of the implementations available on the Internet.

7. Determine how many iterations the simplex method needs to solve the problem

$$\begin{array}{ll} \text{maximize} & \sum_{j=1}^{n} x_j \\ \text{subject to} & 0 \le x_j \le b_j, \ \text{ where } b_j > 0 \text{ for } j = 1, 2, ..., n. \end{array}$$

8. Can we apply the simplex method to solve the knapsack problem (see Example 2 in Section 6.6)? If you answer yes, indicate whether it is a good algorithm for the problem in question; if you answer no, explain why not.

9. $\triangleright$ Prove that no linear programming problem can have exactly $k \ge 1$ optimal solutions unless $k = 1$.

10. If a linear programming problem

$$\begin{array}{ll} \text{maximize} & \sum_{j=1}^{n} c_j x_j \\ \text{subject to} & \sum_{j=1}^{n} a_{ij} x_j \le b_i \ \text{ for } i = 1, 2, ..., m \\ & x_1, x_2, ..., x_n \ge 0 \end{array}$$

is considered as ***primal***, then its ***dual*** is defined as the linear programming problem

$$\begin{array}{ll} \text{minimize} & \sum_{i=1}^{m} b_i y_i \\ \text{subject to} & \sum_{i=1}^{m} a_{ij} y_i \ge c_j \ \text{ for } j = 1, 2, ..., n \\ & y_1, y_2, ..., y_m \ge 0. \end{array}$$

   (a) Express the primal and dual problems in matrix notations.

   (b) Find the dual of the linear programming problem

$$\begin{array}{ll} \text{maximize} & x_1 + 4x_2 - x_3 \\ \text{subject to} & x_1 + x_2 + x_3 \le 6 \\ & x_1 - x_2 - 2x_3 \le 2 \\ & x_1, x_2, x_3 \ge 0. \end{array}$$

   (c) Solve the primal and dual problems and compare the optimal values of their objective functions.

Hints to Exercises 10.1

1. Start at an arbitrary integer point x and investigate whether a neighboring point is a better location for the post office than x is.

2. Sketch the feasible region of the problem in question. Follow this up by either applying the Extreme-Point Theorem or by inspecting level lines, whichever is more appropriate. Both methods were illustrated in the text.

3. Sketch the feasible region of the problem. Then choose values of the parameters c_1 and c_2 to obtain a desired behavior of the objective function's level lines.

4. What is the principal difference between maximizing a linear function, say, $f(x) = 2x$, on a closed vs. semi-open interval, e.g., $0 \leq x \leq 1$ vs. $0 \leq x < 1$?

5. Trace the simplex method on the instances given, as was done for an example in the text.

6. When solving the problem by hand, you might want to start by getting rid of fractional coefficients in the problem's statement. Also, note that the problem's specifics make it possible to replace its equality constraint by one inequality constraint. You were asked to solve this problem directly in Exercises 6.6 (see Problem 8).

7. The specifics of the problem make it possible to see the optimal solution at once. Sketching its feasible region for $n = 2$ or $n = 3$, though not necessary, may help to see both this solution and the number of iterations needed by the simplex method to solve it.

8. Consider separately two versions of the problem: continuous and 0-1 (see Example 2 in Section 6.6).

9. If $x' = (x'_1, x'_2, ..., x'_n)$ and $x'' = (x''_1, x''_2, ..., x''_n)$ are two distinct optimal solutions to the same linear programming problem, what can we say about any point of the line segment with the endpoints at x' and x''? Note that any such point x can be expressed as $x = tx' + (1-t)x'' = (tx'_1 + (1-t)x''_1, tx'_2 + (1-t)x''_2, ..., tx'_n + (1-t)x''_n)$ where $0 \leq t \leq 1$.

10. a. You will need to use the notion of a matrix transpose, defined as the matrix whose rows are the columns of the given matrix.
    b. Apply the general definition to the specific problem given. Note the change from maximization to minimization, the change of the roles played by objective function's coefficients and constraints' right-hand sides, the transposition of the constraints and the reversal of their signs.
    c. You may use either the simplex method or the geometric approach.

Solutions to Exercises 10.1

1. The problem is to find a value of x that minimizes $f(x) = \frac{1}{n}\sum_{i=1}^{n}|x-x_i|$, which can be simplified to minimizing $g(x) = \sum_{i=1}^{n}|x-x_i|$ since $\frac{1}{n}$ is a constant. Here is an iterative improvement algorithm that does this. Select an arbitrary integer location x and compute $g(x)$, then compute $g(x-1)$ and $g(x+1)$. If $g(x-1) < g(x)$ or $g(x+1) < g(x)$, replace x by $x-1$or $x+1$, respectively, and repeat this step with the new value of x; otherwise, return the current value of x as the post office location. Note that since the functions $f(x)$ and $g(x)$ are piecewise linear and convex, the algorithm will stop after a finite number of iterations for any initial integer value of x.

   The solution to the problem is the median of x_1, x_2, ..., x_n, which can be found either by sorting the points given or by a partition-based algorithm (see Section 4.5). Although the iterative improvement algorithm can find the solution faster if the initial value of x happens to be close to the median, it can hardly be considered competitive with either the presorting-based algorithm or quickselect. Also note that the latter work for noninteger input, whereas the iterative improvement algorithm does not.

2. a.

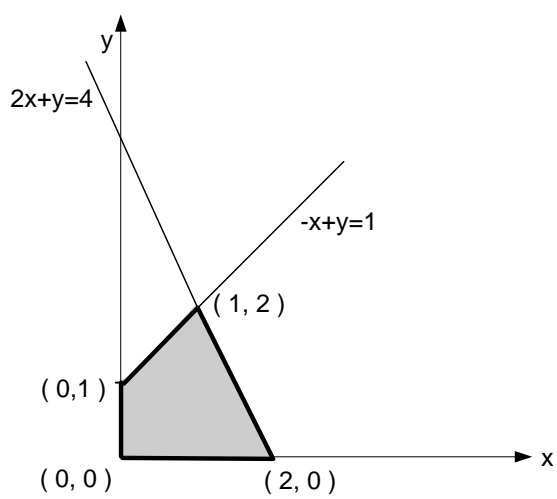

The feasible region of the linear programming problem

$$\begin{array}{rl} \text{maximize} & 3x+y \\ \text{subject to} & -x+y \le 1 \\ & 2x+y \le 4 \\ & x \ge 0, \;\; y \ge 0 \end{array}$$

   is given in the following figure:

   Since the feasible region of the problem is nonempty and bounded, an

optimal solution exists and can be found at one of the extreme points of the feasible region. The extreme points and the corresponding values of the objective function are given in the following table:

Extreme point	Value of $3x + y$
$(0, 0)$	0
$(2, 0)$	6
$(1, 2)$	5
$(0, 1)$	1

Hence, the optimal solution is $x = 2$, $y = 0$, with the corresponding value of the objective function equal to 6.

b.

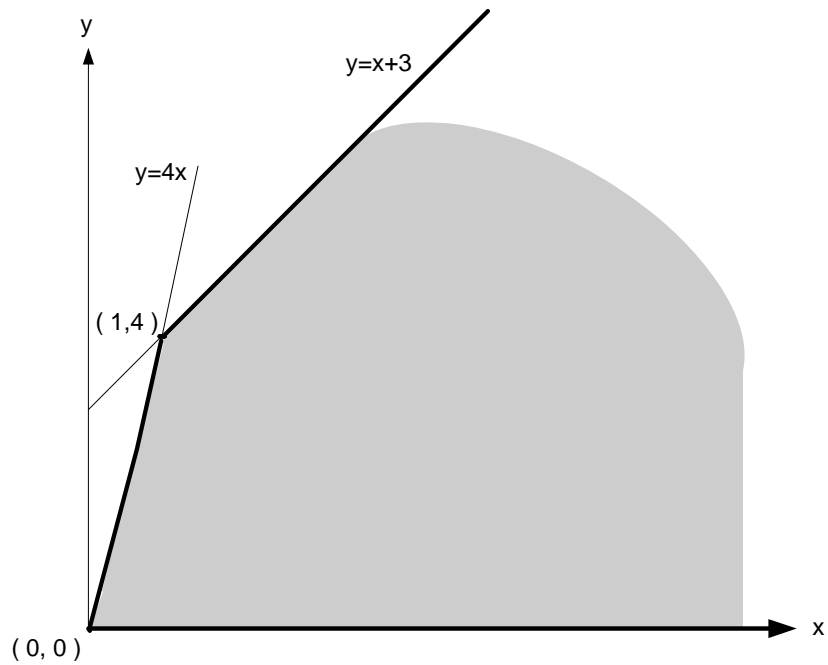

The feasible region of the linear programming problem

$$\begin{array}{rl} \text{maximize} & x + 2y \\ \text{subject to} & 4x \geq y \\ & x + 3 \geq y \\ & x \geq 0, \;\; y \geq 0 \end{array}$$

is given in the following figure:

The feasible region is unbounded. On considering a few level lines $x+2y = z$, it is easy to see that level lines can be moved in the north-east direction, which corresponds to increasing values of z, as far as we wish without losing common points with the feasible region. (Alternatively, we can consider a simple sequence of points, such as $(n, 0)$, which are feasible for any nonnegative integer value of n and make the objective function $z = x + 2y$ as large as we wish as n goes to infinity.) Hence, the problem is unbounded and therefore does not have a finite optimal solution.

3.

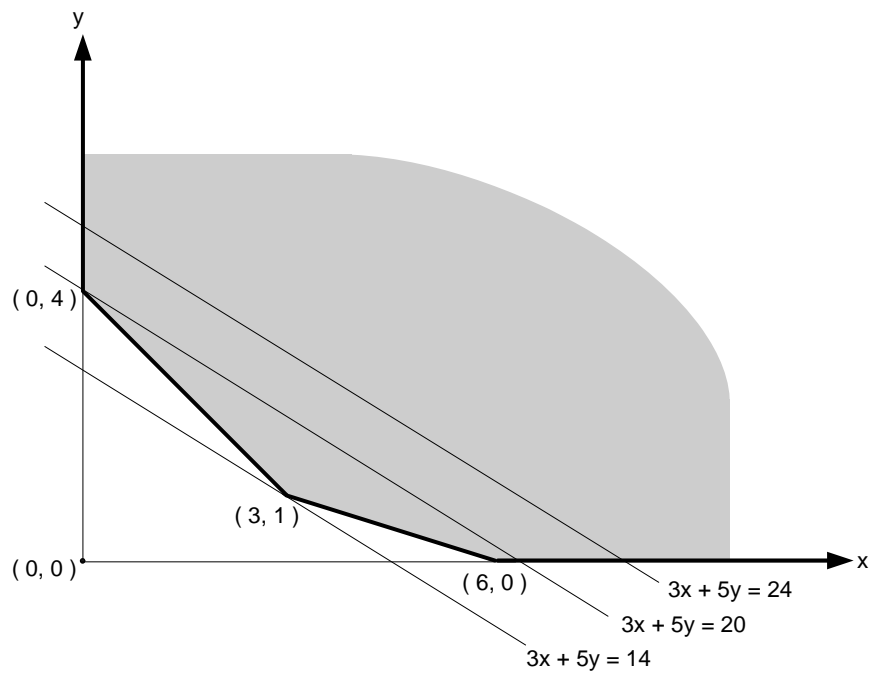

The feasible region of the problem with the constraints $x + y \geq 4$, $x + 3y \geq 6$, $x \geq 0$, $y \geq 0$ is given in Figure 10.3 of Section 10.1:

a. Minimization of $z = c_1x + c_2y$ on this feasible region, with $c_1, c_2 > 0$, pushes level lines $c_1x + c_2y = z$ in the south-west direction. Any family of such lines with a slope strictly between the slopes of the boundary lines $x + y = 4$ and $x + 3y = 6$ will hit the extreme point $(3, 1)$ as the only minimum solution to the problem. For example, as mentioned in Section 10.1, we can minimize $3x + 5y$ among infinitely many other possible answers.

b. For a linear programming problem to have infinitely many solutions, the optimal level line of its objective function must contain a line segment that is a part of the feasible region's boundary. Hence, there are four qualitatively distinct answers:

i. minimize $1 \cdot x + 0 \cdot y$ (or, more generally, any objective function of the form $c \cdot x + 0 \cdot y$, where $c > 0$);

ii. minimize $x + y$ (or, more generally, any objective function of the form $cx + cy$, where $c > 0$);

iii. minimize $x + 3y$ (or, more generally, any objective function of the form $cx + 3cy$, where $c > 0$);

iv. minimize $0 \cdot x + 1 \cdot y$ (or, more generally, any objective function of the form $0 \cdot x + c \cdot y$, where $c > 0$).

c. Among infinitely many examples, there are the following: $-1 \cdot x + -1 \cdot y$, $-1 \cdot x + 0 \cdot y$, $0 \cdot x - 1 \cdot y$.

4. The problem with the strict inequalities does not have an optimal solution: The objective function values of any sequence of feasible points approaching $x_1 = 3$, $x_2 = 1$ (the optimal solution to Problem (10.2) in the text) will approach $z = 14$ as its limit, but this value will not be attained at any feasible point of the problem with the strict inequalities.

5. a. The standard form of the problem given is

$$\begin{array}{ll} \text{maximize} & 3x + y \\ \text{subject to} & -x + y + u \qquad = 1 \\ & 2x + y + \quad\; + v = 4 \\ & x, y, u, v \geq 0. \end{array}$$

Here are the tableaux generated by the simplex method in solving this problem:

	x	y	u	v		
u	−1	1	1	0	1	
← v	2	1	0	1	4	$\theta_v = \frac{4}{2}$
	−3	−1	0	0	0	

↑

	x	y	u	v	
u	0	$\frac{3}{2}$	1	$\frac{1}{2}$	3
x	1	$\frac{1}{2}$	0	$\frac{1}{2}$	2
	0	$\frac{1}{2}$	0	$\frac{3}{2}$	6

The optimal solution found is $x = 2$, $y = 0$, with the maximal value of the objective function equal to 6.

b. The standard form of the problem given is

$$\begin{array}{ll} \text{maximize} & x + 2y \\ \text{subject to} & -4x + y + u \qquad = 0 \\ & -x + y + \quad\; + v = 3 \\ & x, y, u, v \geq 0. \end{array}$$

Here are the tableaux generated by the simplex method in solving this problem:

	x	y	u	v		
u	−4	1	1	0	0	$\theta_u = \frac{0}{1}$
v	−1	1	0	1	3	$\theta_v = \frac{3}{1}$
	−1	−2	0	0	0	

	x	y	u	v		
y	−4	1	1	0	0	
v	3	0	−1	1	3	$\theta_v = \frac{3}{3}$
	−9	0	2	0	0	

	x	y	u	v	
y	0	1	$-\frac{1}{3}$	$\frac{4}{3}$	4
x	1	0	$-\frac{1}{3}$	$\frac{1}{3}$	1
	0	0	−1	3	9

Since there are no positive elements in the pivot column of the last tableau, the problem is unbounded.

6. a. To simplify the task of getting an initial basic feasible solution here, we can replace the equality constraint $x + y + z = 100$ by the inequality $x + y + z \leq 100$, because an optimal solution (x^*, y^*, z^*) to the problem with the latter constraint must satisfy the former one.. (Otherwise, we would've been able to increase the maximal value of the objective function by increasing the value of z^*.) then, after an optional replacement of the objective function and the constraints by the equivalent ones without fractional coefficients, the problem can be presented in the standard form as follows

$$\begin{aligned} \text{maximize} \quad & 10x + 7y + 3z \\ \text{subject to} \quad & x + y + z + u = 100 \\ & 3x - y + \qquad + v \quad = 0 \\ & x + y - 4z + \qquad + w = 0 \\ & x, y, z, u, v, w \geq 0. \end{aligned}$$

Here are the tableaux generated by the simplex method in solving this problem:

		x	y	z	u	v	w		
	u	1	1	1	1	0	0	100	$\theta_u = \frac{100}{1}$
←	v	3	−1	0	0	1	0	0	$\theta_v = \frac{0}{3}$
	w	1	1	−4	0	0	1	0	$\theta_w = \frac{0}{1}$
		−10	−7	−3	0	0	0	0	
		↑							

		x	y	z	u	v	w		
	u	0	$\frac{4}{3}$	1	1	$-\frac{1}{3}$	0	100	$\theta_u = \frac{100}{4/3}$
	x	1	$-\frac{1}{3}$	0	0	$\frac{1}{3}$	0	0	
←	w	0	$\frac{4}{3}$	−4	0	$-\frac{1}{3}$	1	0	$\theta_w = \frac{0}{4/3}$
		0	$-\frac{31}{3}$	−3	0	$\frac{10}{3}$	0	0	
			↑						

	x	y	z	u	v	w		
$\leftarrow$ u	0	0	5	1	0	-1	100	$\theta_u = \frac{100}{5}$
x	1	0	-1	0	$\frac{1}{4}$	$\frac{1}{4}$	0	
y	0	1	-3	0	$-\frac{1}{4}$	$\frac{3}{4}$	0	
	0	0	-34	0	$\frac{3}{4}$	$\frac{31}{4}$	0	

$\uparrow$

	x	y	z	u	v	w	
z	0	0	1	$\frac{1}{5}$	0	$-\frac{1}{5}$	20
x	1	0	0	$\frac{1}{5}$	$\frac{1}{4}$	$\frac{1}{20}$	20
y	0	1	0	$\frac{3}{5}$	$-\frac{1}{4}$	$\frac{3}{20}$	60
	0	0	0	$\frac{34}{5}$	$\frac{3}{4}$	$\frac{19}{20}$	680

The optimal solution found is $x = 20$, $y = 60$, $z = 20$, with the maximal value of the objective function equal to 680.

7. The optimal solution to the problem is $x_1 = b_1, ..., x_n = b_n$. After introducing a slack variable s_i in the ith inequality $x_i = b_i$ to get to the standard form and starting with $x_1 = 0, ..., x_n = 0$, $s_1 = b_1, ..., s_n = b_n$, the simplex method will need n iterations to get to an optimal solution $x_1 = b_1, ..., x_n = b_n, s_1 = 0, ..., s_n = 0$. It follows from the fact that on each iteration the simplex method replaces only one basic variable. Here, on each of its n iterations, it will replace some slack variable s_i by the corresponding x_i.

8. The continuous version of the knapsack problem can be solved by the simplex method, because it is a special case of the general linear programming problem (see Example 2 in Section 6.6). However, it is hardly a good method for solving this problem because it can be solved more efficiently by a much simpler algorithm based on the greedy approach. You may want to design such an algorithm by yourself before looking it up in the book.
   The 0-1 version of the knapsack problem cannot be solved by the simplex method because of the integrality (0-1) constraints imposed on the problem's variables.

9. The assertion follows immediately from the fact that if $x' = (x'_1, ..., x'_n)$ and $x'' = (x''_1, ..., x''_n)$ are two distinct optimal solutions to the same linear programming problem, then any of the infinite number of points of the line segment with endpoints at x' and x'' will be an optimal solution to this problem as well. Indeed, let x^t be such a point:

$$x^t = tx' + (1-t)x'' = (tx'_1 + (1-t)x''_1, ..., tx'_n + (1-t)x''_n), \text{ where } 0 \le t \le 1.$$

First, x^t will satisfy all the constraints of the problem, whether they are linear inequalities or linear equations, because both x' and x'' do. Indeed, let the ith constraint be inequality $\sum_{j=1}^n a_{ij}x_j \le b_i$. Then $\sum_{j=1}^n a_{ij}x'_j \le b_i$ and $\sum_{j=1}^n a_{ij}x''_j \le b_i$. Multiplying these inequalities by t and $1-t$, respectively, and adding the results, we obtain

$$t\sum_{j=1}^n a_{ij}x'_j + (1-t)\sum_{j=1}^n a_{ij}x''_j \le tb_i + (1-t)b_i$$

or

$$\sum_{j=1}^n (ta_{ij}x'_j + (1-t)a_{ij}x''_j) = \sum_{j=1}^n a_{ij}(tx'_j + (1-t)x''_j) = \sum_{j=1}^n a_{ij}x^t_j \le b_i,$$

i.e., x satisfies the inequality. The same argument holds for inequalities $\sum_{j=1}^n a_{ij}x_j \ge b_i$ and equations $\sum_{j=1}^n a_{ij}x_j = b_i$.
Second, $x^t = tx' + (1-t)x''$ will maximize the value of the objective function. Indeed, if the maximal value of the objective function is z^*, then

$$\sum_{j=1}^n c_jx'_j = z^* \quad \text{and} \quad \sum_{j=1}^n c_jx''_j = z^*.$$

Multiplying these equalities by t and $1-t$, respectively, and adding the results, we will obtain

$$t\sum_{j=1}^n c_jx'_j + (1-t)\sum_{j=1}^n c_jx''_j = tz^* + (1-t)z^*$$

or

$$\sum_{j=1}^n (tc_jx'_j + (1-t)c_jx''_j) = \sum_{j=1}^n c_j(tx'_j + (1-t)x''_j) = \sum_{j=1}^n c_jx^t_j = z^*.$$

I.e., we proved that x^t does maximize the objective function and hence will be an optimal solution to the problem in question for any $0 \le t \le 1$.

Note: What we actually proved is the fact that the set of optimal solutions to a linear programming problem is convex. And any nonempty convex set can contain either a single point or infinitely many points.

10. a. A linear programming problem

$$\begin{array}{ll} \text{maximize} & \sum_{j=1}^{n} c_j x_j \\ \text{subject to} & \sum_{j=1}^{n} a_{ij} x_j \leq b_i \quad \text{for } i = 1, 2, ..., m \\ & x_1, x_2, ..., x_n \geq 0 \end{array}$$

can be compactly written using the matrix notations as follows:

$$\begin{array}{ll} \text{maximize} & cx \\ \text{subject to} & Ax \leq b \\ & x \geq 0, \end{array}$$

where

$$c = \begin{bmatrix} c_1 & ... & c_n \end{bmatrix}, \qquad x = \begin{bmatrix} x_1 \\ \vdots \\ x_n \end{bmatrix}, \qquad A = \begin{bmatrix} a_{11} & ... & a_{1n} \\ \vdots & & \vdots \\ a_{m1} & ... & a_{mn} \end{bmatrix}, \qquad b = \begin{bmatrix} b_1 \\ \vdots \\ b_m \end{bmatrix},$$

$Ax \leq b$ holds if and only if each coordinate of the product Ax is less than or equal to the corresponding coordinate of vector b, and $x \geq 0$ is shorthand for the nonnegativity requirement for all the variables. The ***dual*** can be written as follows:

$$\begin{array}{ll} \text{minimize} & b^T y \\ \text{subject to} & A^T y \geq c^T \\ & y \geq 0, \end{array}$$

where b^T is the transpose of b (i.e., $b^T = [b_1, ..., b_m]$), c^T is the transpose of c (i.e., c^T is the column-vector made up of the coordinates of the row-vector c), A^T is the transpose of A (i.e., the $n \times m$ matrix whose jth row is the jth column of matrix A, $j = 1, 2, ..., n$), and y is the vector-column of m new unknowns $y_1, ..., y_m$.

b. The dual of the linear programming problem

$$\begin{array}{ll} \text{maximize} & x_1 + 4x_2 - x_3 \\ \text{subject to} & x_1 + x_2 + x_3 \leq 6 \\ & x_1 - x_2 - 2x_3 \leq 2 \\ & x_1, x_2, x_3 \geq 0 \end{array}$$

is

$$\begin{array}{ll} \text{minimize} & 6y_1 + 2y_2 \\ \text{subject to} & y_1 + y_2 \geq 1 \\ & y_1 - y_2 \geq 4 \\ & y_1 - 2y_2 \geq -1 \\ & y_1, y_2 \geq 0. \end{array}$$

c. The standard form of the primal problem is

$$\begin{array}{rl} \text{maximize} & x_1 + 4x_2 - x_3 \\ \text{subject to} & x_1 + x_2 + x_3 + x_4 \qquad\quad = 6 \\ & x_1 - x_2 - 2x_3 + \qquad x_5 = 2 \\ & x_1, x_2, x_3, x_4, x_5 \geq 0. \end{array}$$

The simplex method yields the following tableaux:

	x_1	x_2	x_3	x_4	x_5		
← x_4	1	1	1	1	0	6	$\theta_{x_4} = \frac{6}{1}$
x_5	1	−1	−2	0	1	2	
	−1	−4	1	0	0	0	

↑

	x_1	x_2	x_3	x_4	x_5	
x_2	1	1	1	1	0	6
x_5	2	0	−1	1	1	8
	3	0	5	4	0	24

The found optimal solution is $x_1 = 0$, $x_2 = 6$, $x_3 = 0$.

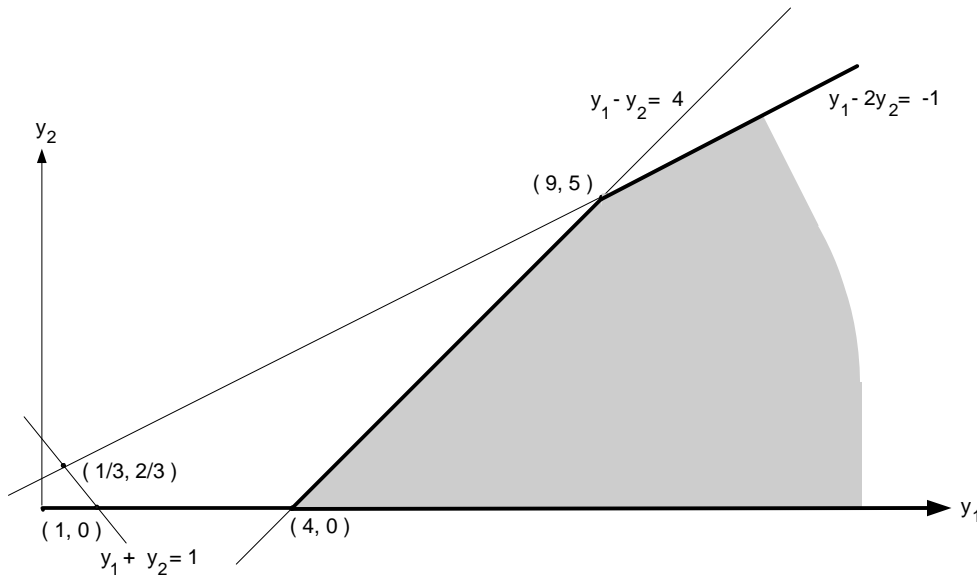

Since the dual problem has just two variables, it is easier to solve it

geometrically. Its feasible region is presented in the following figure:

Although it is unbounded, the minimization problem in question does have a finite optimal solution $y_1 = 4$, $y_2 = 0$. Note that the optimal values of the objective functions in the primal and dual problems are equal to each other:

$$0 + 4 \cdot 6 - 0 = 6 \cdot 4 + 2 \cdot 0.$$

This is the principal assertion of the Duality Theorem, one of the most important facts in linear programming theory.

Exercises 10.2

1. Since maximum-flow algorithms require processing edges in both directions, it is convenient to modify the adjacency matrix representation of a network as follows: If there is a directed edge from vertex i to vertex j of capacity u_{ij}, then the element in the ith row and the jth column is set to u_{ij}, and the element in the jth row and the ith column is set to $-u_{ij}$; if there is no edge between vertices i and j, both these elements are set to zero. Outline a simple algorithm for identifying a source and a sink in a network presented by such a matrix and indicate its time efficiency.

2. Apply the shortest-augmenting path algorithm to find a maximum flow and a minimum cut in the following networks:
   a.

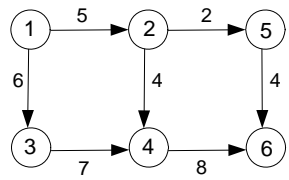

   b.

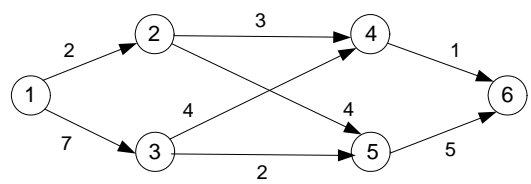

3. a. Does the maximum-flow problem always have a unique solution? Would your answer be different for networks with different capacities on all their edges?

   b. Answer the same questions for the minimum-cut problem of finding a cut of the smallest capacity in a given network.

4. a. Explain how the maximum-flow problem for a network with several sources and sinks can be transformed to the same problem for a network with a single source and a single sink.

   b. Some networks have capacity constraints on flow amounts that can flow through their intermediate vertices. Explain how the maximum-flow problem for such a network can be transformed to the maximum-flow problem for a network with edge capacity constraints only.

5. ▷ Consider a network that is a rooted tree, with the root as its source, the leaves as its sinks, and all the edges directed along the paths from the

root to the leaves. Design an efficient algorithm for finding a maximum flow in such a network What is the time efficiency of your algorithm?

6. ▷ a. Prove equality (10.9).

   ▷ b. Prove that for any flow in a network and any cut in it, the value of the flow is equal to the flow across the cut (see equality (10.12)). Explain the relationship between this property and equality (10.9).

7. a. Express the maximum-flow problem for the network of Figure 10.4 as a linear programming problem.

   b. Solve this linear programming problem by the simplex method.

8. As an alternative to the shortest-augmenting-path algorithm, Edmonds and Karp [Edm72] suggested the maximal-augmenting-path algorithm in which a flow is augmented along the path that increases the flow by the largest amount. Implement both these algorithms in the language of your choice and perform an empirical investigation of their relative efficiency.

9. Write a report on a more advanced maximum-flow algorithm such as (i) Dinitz's algorithm, (ii) Karzanov's algorithm, (iii) Malhotra-Kamar-Maheshwari algorithm, or (iv) Goldberg-Tarjan algorithm.

10. *Dining problem* Several families go out to dinner together. To increase their social interaction, they would like to sit at tables so that no two members of the same family are at the same table. Show how to find a seating arrangement that meets this objective (or prove that no such arrangement exists) by using a maximum flow problem. Assume that the dinner contingent has p families and that the ith family has a_i members. Also assume that q tables are available and the jth table has a seating capacity of b_j [Ahu93].

Hints to Exercises 10.2

1. What properties of the adjacency matrix elements stem from the source and sink definitions, respectively?

2. See the algorithm and an example illustrating it in the text.

3. Of course, the value (capacity) of an optimal flow (cut) is the same for any optimal solution. The question is whether distinct flows (cuts) can yield the same optimal value.

4. a. Add extra vertices and edges to the network given.

   b. If an intermediate vertex has a constraint on a flow amount that can flow through it, split the vertex into two.

5. Take advantage of the recursive structure of a rooted tree.

6. a. Sum the equations expressing the flow-conservation requirement.

   b. Sum the equations defining the flow value and flow-conservation requirements for the vertices in set X inducing the cut.

7. a. Use template (10.11) given in the text.

   b. Use either an add-on tool of your spreadsheet or some software available on the Internet.

8. n/a

9. n/a

10. Use edge capacities to impose the problem's constraints. Also, take advantage of the solution to Problem 4a.

Solutions to Exercises 10.2

1. The definition of a source implies that a vertex is a source if and only if there are no negative elements in its row in the modified adjacency matrix. Similarly, the definition of a sink implies that a vertex is a sink if and only if there are no positive elements in its row of the modified adjacency matrix. Thus a simple scan of the adjacency matrix rows solves the problem in $O(n^2)$ time, where n is the number of vertices in the network.

2. a.

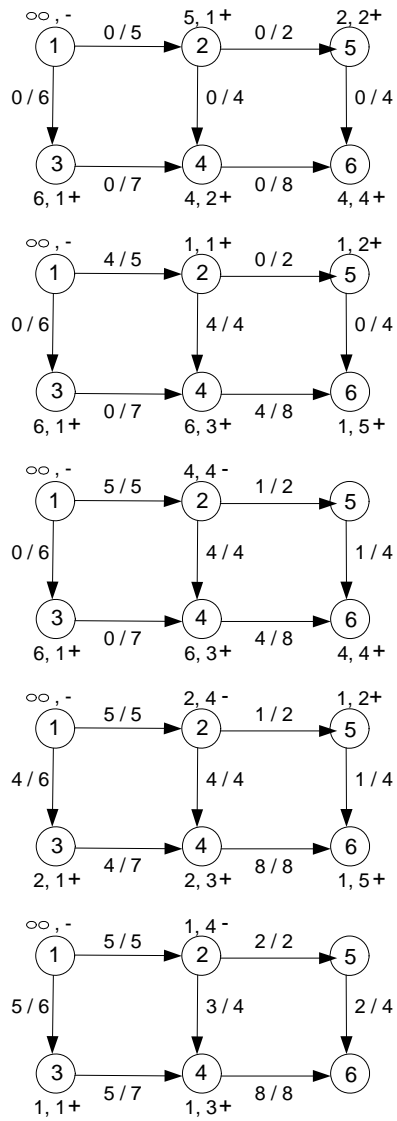

Here is an application of the shortest-augmenting path algorithm to the network of Problem 2a:

The maximum flow is shown on the last diagram above. The minimum cut found is $\{(2,5\},(4,6)\}$.

b.

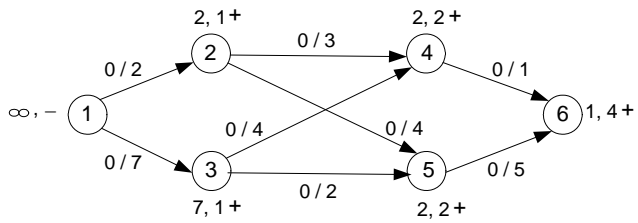

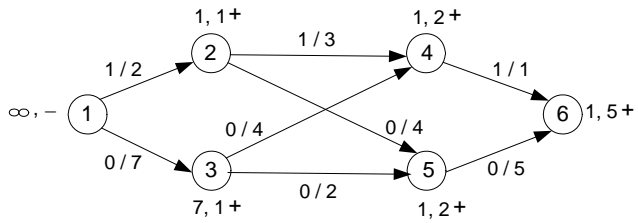

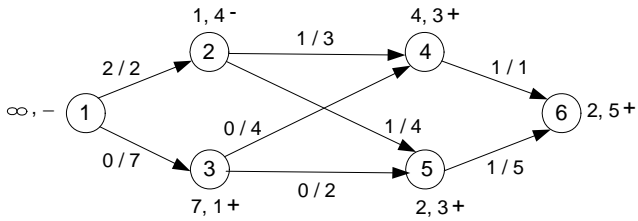

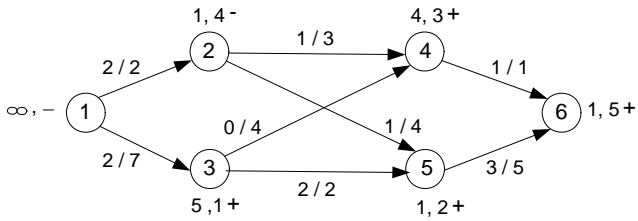

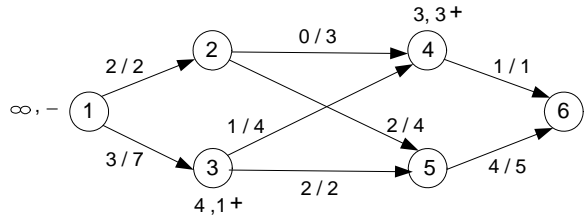

Here is an application of the shortest-augmenting path algorithm to the network of Problem 10.2b:

The maximum flow of value 5 is shown on the last diagram above. The

minimum cut found is $\{(1,2),(3,5),(4,6)\}$.

3. a.

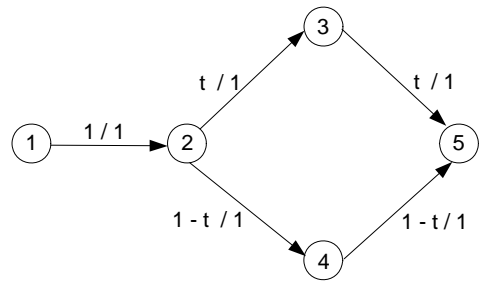

The maximum-flow problem may have more than one optimal solution. In fact, there may be infinitely many of them if we allow (as the definition does) non-integer edge flows. For example, for any $0 \le t \le 1$, the flow depicted in the diagram below is a maximum flow of value 1. Exactly two of them—for $t = 0$ and $t = 1$—are integer flows.

The answer does not change for networks with distinct capacities: e.g., consider the previous example with the capacities of edges $(2,3)$, $(3,5)$, $(2,4)$, and $(4,5)$ changed to, say, $2, 3, 4$, and 5, respectively.

b.

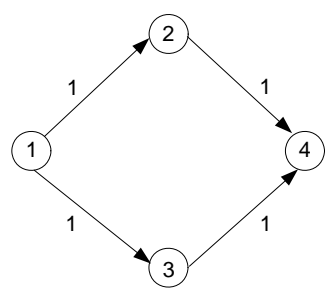

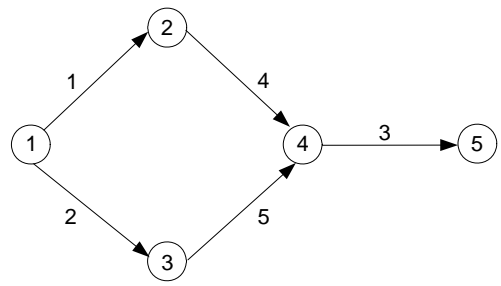

The answer for the number of distinct minimum cuts is analogous to that for maximum flows: there can be more than one of them in the same network (though, of course, their number must always be finite because the number of all edge subsets is finite to begin with). For example, the network

has four minimum cuts: $\{(1,2),(1,3)\}$, $\{(1,2),(3,4)\}$, $\{(1,3),(2,4)\}$, and $\{(2,4),(3,4)\}$. The answer does not change for networks with distinct edge

capacities. For example, the network

has two minimum cuts: $\{(1,2),(1,3)\}$ and $\{(4,5)\}$.

4. a. Add two vertices to the network given to serve as the source and sink of the new network, respectively. Connect the new source to each of the original sources and each of the original sinks to the new sink with edges of some large capacity M. (It suffices to take M greater than or equal to the sum of the capacities of the edges leaving each source of the original network.)

   b.

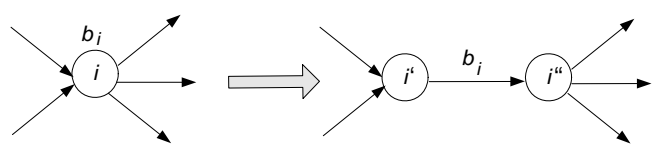

Replace each intermediate vertex i with an upper bound b_i on a flow amount that can flow through it with two vertices i' and i'' connected by an edge of capacity b_i as shown below:

   Note that all the edges entering and leaving i in the original network should enter i' and leave i'', respectively, in the new one.

5. The problem can be solved by calling *TreeFlow*$(T(r),\infty)$, where
   Algorithm *TreeFlow*$(T(r),v)$
   //Finds a maximum flow for tree $T(r)$ rooted at r,
   //whose value doesn't exceed v (available at the root),
   //and returns its value
   if r is a leaf *maxflowval* $\leftarrow v$
   else
       maxflowval $\leftarrow 0$
       for every child c of r **do**
           $x_{rc} \leftarrow$ *TreeFlow*$(T(c),\min\{u_{rc},v\})$
           $v \leftarrow v - x_{rc}$
           maxflowval $\leftarrow$ *maxflowval* $+ x_{rc}$
   return *maxflowval*

The efficiency of the algorithm is clearly linear because a $\Theta(1)$ call is made for each of the nodes of the tree.

6. a. Adding the $n-2$ equalities expressing the flow conservation requirements yields

$$\sum_{i=2}^{n-1}\sum_{j} x_{ji} = \sum_{i=2}^{n-1}\sum_{j} x_{ij}.$$

For any edge from an intermediate vertex p to an intermediate vertex q $(2 \le p, q \le n-1)$, the edge flow x_{pq} occurs once in both the left- and right-hand sides of the last equality and hence will cancel out. The remaining terms yield:

$$\sum_{i=2}^{n-1} x_{1i} = \sum_{i=2}^{n-1} x_{in}.$$

Adding x_{1n} to both sides of the last equation, if there is an edge from source 1 to sink n, results in the desired equality:

$$\sum_{i} x_{1i} = \sum_{i} x_{in}.$$

b. Summing up the flow-value definition $v = \sum_j x_{1j}$ and the flow-conservation requirement $\sum_j x_{ji} = \sum_j x_{ij}$ for every $i \in X$ $(i > 1)$, we obtain

$$v + \sum_{i:\ i\in X,\ i>1} \sum_{j} x_{ji} = \sum_{j} x_{1j} + \sum_{i:\ i\in X,\ i>1} \sum_{j} x_{ij},$$

or, since there are no edges entering the source,

$$v + \sum_{i\in X}\sum_{j} x_{ji} = \sum_{i\in X}\sum_{j} x_{ij}.$$

Moving the summation from the left-hand side to the right-hand side and splitting the sum into the sum over the vertices in X and the sum over the vertices in $\bar{X}$, we obtain:

$$\begin{aligned} v &= \sum_{i\in X}\sum_{j} x_{ij} - \sum_{i\in X}\sum_{j} x_{ji} \\ &= \sum_{i\in X}\sum_{j\in X} x_{ij} + \sum_{i\in X}\sum_{j\in \bar{X}} x_{ij} - \sum_{i\in X}\sum_{j\in X} x_{ji} - \sum_{i\in X}\sum_{j\in \bar{X}} x_{ji} \\ &= \sum_{i\in X}\sum_{j\in \bar{X}} x_{ij} - \sum_{i\in X}\sum_{j\in \bar{X}} x_{ji}, \qquad \text{Q.E.D.} \end{aligned}$$

Note that equation (10.9) expresses this general property for two special cuts: $C_1(X_1, \bar{X}_1)$ induced by $X_1 = \{1\}$ and $C_2(X_2, \bar{X}_2)$ induced by $X_2 = V - \{n\}$.

7. a.

$$\begin{array}{ll} \text{maximize} & v = x_{12} + x_{14} \\ \\ \text{subject to} & x_{12} - x_{23} - x_{25} = 0 \\ & x_{23} + x_{43} - x_{36} = 0 \\ & x_{14} - x_{43} = 0 \\ & x_{25} - x_{56} = 0 \\ & 0 \le x_{12} \le 2 \\ & 0 \le x_{14} \le 3 \\ & 0 \le x_{23} \le 5 \\ & 0 \le x_{25} \le 3 \\ & 0 \le x_{36} \le 2 \\ & 0 \le x_{43} \le 1 \\ & 0 \le x_{56} \le 4. \end{array}$$

b. The optimal solution is $x_{12} = 2$, $x_{14} = 1$, $x_{23} = 1$, $x_{25} = 1$, $x_{36} = 2$, $x_{43} = 1$, $x_{56} = 1$.

8. n/a

9. n/a

10.

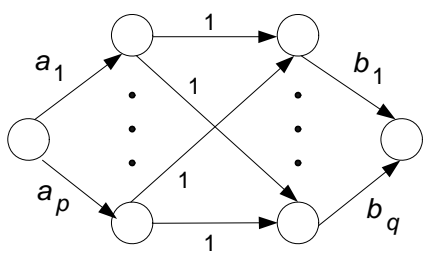

Solve the maximum flow problem for the following network:

If the maximum flow value is equal to $\sum_{i=1}^{p} a_i$, then the problem has a solution indicated by the full edges of capacity 1 in the maximum flow; otherwise, the problem does not have a solution.

Exercises 10.3

1. For each matching shown below in bold, find an augmentation or explain why no augmentation exists.

a.

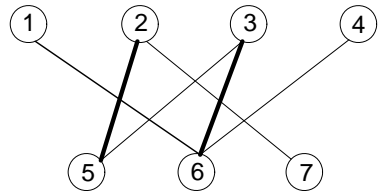

b.

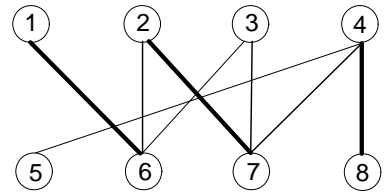

2.

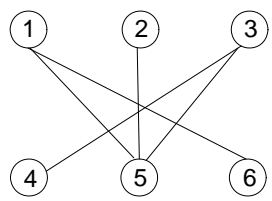

Apply the maximum-matching algorithm to the following bipartite graph:

3. a. What is the largest and what is the smallest possible cardinality of a matching in a bipartite graph $G = \langle V, U, E \rangle$ with n vertices in each vertex set V and U and at least n edges?

   b. What is the largest and what is the smallest number of distinct solutions the maximum-cardinality matching problem can have for a bipartite graph $G = \langle V, U, E \rangle$ with n vertices in each vertex set V and U and at least n edges?

4. a.

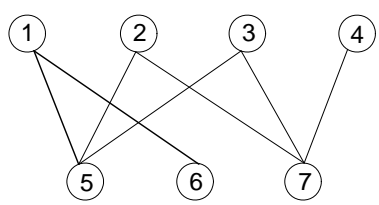

Hall's Marriage Theorem asserts that a bipartite graph $G = \langle V, U, E \rangle$ has a matching that matches all vertices of the set V if and only if for each subset $S \subseteq V$, $|R(S)| \geq |S|$ where $R(S)$ is the set of all vertices adjacent to a vertex in S. Check this property for the following graph with (i) $V = \{1, 2, 3, 4\}$ and (ii) $V = \{5, 6, 7\}$.

b. You have to devise an algorithm that returns "yes" if there is a matching in a bipartite graph $G = \langle V, U, E \rangle$ that matches all vertices in V and returns "no" otherwise. Would you base your algorithm on checking the condition of Hall's Marriage Theorem?

5. Suppose there are five committees A, B, C, D, and E composed of six persons a, b, c, d, e, and f as follows: committee A's members are b and e; committee B's members are b, d, and e; committee C's members are a, c, d, e, and f; committee D's members are b, d, and e; committee E's members are b and e. Is there a ***system of distinct representatives***, i.e., is it possible to select a representative from each committee so that all the selected persons are distinct?

6. Show how the maximum-cardinality-matching problem for a bipartite graph can be reduced to the maximum-flow problem discussed in Section 10.2.

7. Consider the following greedy algorithm for finding a maximum matching in a bipartite graph $G = \langle V, U, E \rangle$: Sort all the vertices in nondecreasing order of their degrees. Scan this sorted list to add to the current matching (initially empty) the edge from the list's free vertex to an adjacent free vertex of the lowest degree. If the list's vertex is matched or if there are no adjacent free vertices for it, the vertex is simply skipped. Does this algorithm always produce a maximum matching in a bipartite graph?

8. Design a linear-time algorithm for finding a maximum matching in a tree.

9. Implement the maximum-matching algorithm of this section in the language of your choice. Experiment with its performance on bipartite graphs with n vertices in each of the vertex sets and randomly generated edges (in both dense and sparse modes) to compare the observed running time with the algorithm's theoretical efficiency.

10. *Domino puzzle* A domino is a 2×1 tile that can be oriented either horizontally or vertically. A tiling of a given board composed of 1×1 squares is covering it with dominoes exactly and without overlap. Is it possible to tile with dominoes an 8×8 board without two unit squares at its diagonally opposite corners?

Hints to Exercises 10.3

1. You may but do not have to use the algorithm described in the section.

2. See an application of this algorithm to another bipartite graph in the section.

3. The definition of a matching and its cardinality should lead you to the answers to these questions with no difficulty.

4. a. You do not have to check the inequality for each subset S of V if you can point out a subset for which the inequality does not hold. Otherwise, fill in a table for all the subsets S of the indicated set V with columns for S, $R(S)$, and $|R(S)| \geq |S|$.

   b. Think time efficiency.

5. Reduce the problem to finding a maximum matching in a bipartite graph.

6. Transform a given bipartite graph into a network by making vertices of the former be intermediate vertices of the latter.

7. Since this greedy algorithm is arguably simpler than the augmenting path algorithm given in the section, should we expect a positive or negative answer? Of course, this point cannot be substituted for a more specific argument or a counterexample.

8. Start by presenting a tree given as a BFS tree.

9. For pointers regarding an efficient implementation of the algorithm, see [Pap82, Section 10.2].

10. Although not necessary, thinking about the problem as one dealing with matching squares of a chessboard might lead you to a short and elegant proof that this well-known puzzle has no solution.

Solutions to Exercises 10.3

1. a.

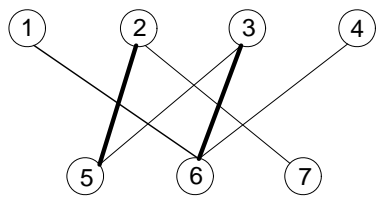

The matching given in the exercise is reproduced below:

Its possible augmentations are:

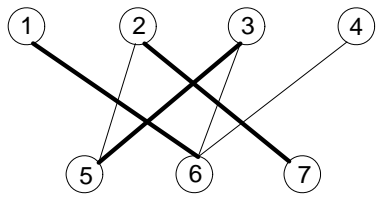

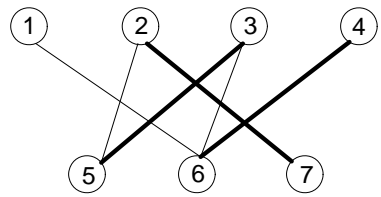

b.

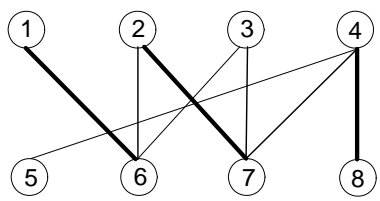

No augmentation of the matching given in part b (reproduced below) is possible.

This conclusion can be arrived at either by applying the maximum-matching algorithm or by simply noting that only one of vertices 5 and 8 can be matched (and, hence, no more than three of vertices 5, 6, 7, and 8 can be matched in any matching).

2. Here is a trace of the maximum-matching algorithm applied to the bipartite graph in question:

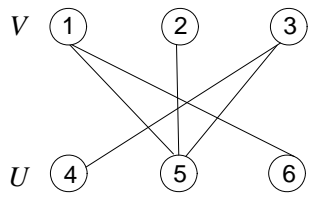

Queue: 1 2 3

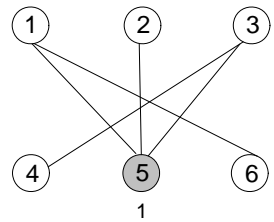

Queue: 1 2 3
↑
Augment from 5

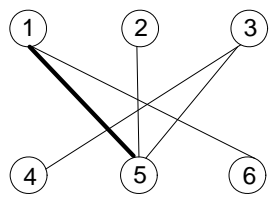

Queue: 2 3

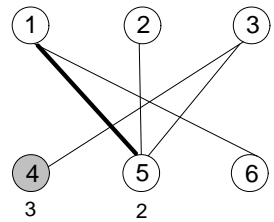

Queue: 2 3 5
↑ ↑
Augment from 4

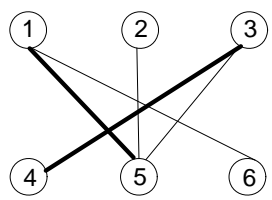

Queue: 2

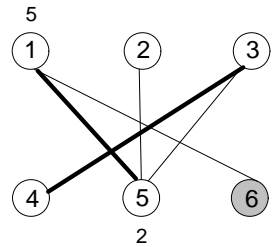

Queue: 2 5 1
↑ ↑ ↑
Augment from 6

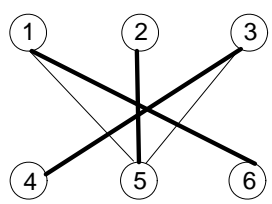

No free vertices ⇒ maximum (here perfect) matching

3. a. The largest cardinalilty of a matching is n when all the vertices of a graph are matched (perfect matching). For example, if $V = \{v_1, v_2, ..., v_n\}$,

$U = \{u_1, u_2, ..., u_n\}$ and $E = \{(v_1, u_1), (v_2, u_2), ..., (v_n, u_n)\}$, then $M = E$ is a perfect matching of size n.
The smallest cardinality of a matching is 1. (It cannot be zero because the number of edges is assumed to be at least $n \geq 1$.) For example, in the bipartite graph with $V = \{v_1, v_2, ..., v_n\}$, $U = \{u_1, u_2, ..., u_n\}$, and $E = \{(v_1, u_1), (v_1, u_2), ..., (v_1, u_n)\}$, the size of any matching is 1.

b. Consider $K_{n,n}$, the bipartite graph in which each of the n vertices in V is connected to each of the n vertices in U. To obtain a perfect matching, there are n possible mates for vertex v_1, $n-1$ possible remaining mates for v_2, and so on until there is just one possible remaining mate for v_n. Therefore the total number of distinct perfect matchings for $K_{n,n}$ is $n(n-1)...1 = n!$.

The smallest number of distinct maximum matchings is 1. For example, if $V = \{v_1, v_2, ..., v_n\}$, $U = \{u_1, u_2, ..., u_n\}$, and $E = \{(v_1, u_1), (v_2, u_2), ..., (v_n, u_n)\}$, $M = E$ is the only perfect (and hence maximum) matching.

4. a. (i) For $V = \{1, 2, 3, 4\}$, the inequality obviously fails for $S = V$ since $|R(S)| = |U| = 3$ while $|S| = 4$.
Hence, according to Hall's Marriage Theorem, there is no matching that matches all the vertices of the set $\{1, 2, 3, 4\}$.

(ii) For subsets S of $V = \{5, 6, 7\}$, we have the following table:

S	$R(S)$	$\lvert R(S)\rvert \geq \lvert S\rvert$
{5}	{1,2,3}	$3 \geq 1$
{6}	{1}	$1 \geq 1$
{7}	{2,3,4}	$3 \geq 1$
{5,6}	{1,2,3}	$3 \geq 2$
{5,7}	{1,2,3,4}	$4 \geq 2$
{6,7}	{1,2,3,4}	$4 \geq 2$
{5,6,7}	{1,2,3,4}	$4 \geq 3$

Hence, according to Hall's Marriage Theorem, there is a matching that matches all the vertices of the set $\{5, 6, 7\}$. (Obviously, such a matching must be maximal.)

b. Since Hall's theorem requires checking an inequality for each subset $S \subseteq V$, the worst-case time efficiency of an algorithm based on it would be in $\Omega(2^{|V|})$. A much better solution is to find a maximum matching M^* (e.g., by the section's algorithm) and return "yes" if $|M^*| = |V|$ and "no" otherwise.

5.

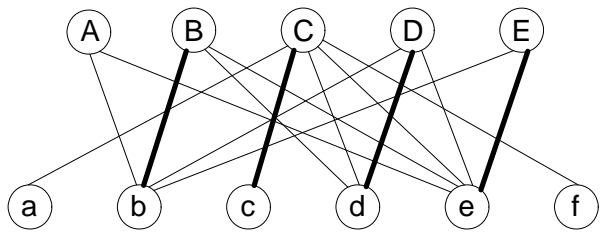

It is convenient to model the situation by a bipartite graph $G = \langle V, U, E \rangle$ where V represents the committees, U represents the committee members, and $(v, u) \in E$ if and only if u belongs to committee v:

There exists no matching that would match all the vertices of the set V. One way to prove it is based on Hall's Marriage Theorem (see Problem 4) whose necessary condition is violated for set $S = \{A, B, D, E\}$ with $R(S) = \{b, d, e\}$. Another way is to select a matching such as $M = \{(B, b), (C, c), (D, d), (E, e)\}$ (shown in bold) and check that the maximum-matching algorithm fails to find an augmenting path for it.

6. Add one source vertex s and connect it to each of the vertices in the set V by directed edges leaving s. Add one sink vertex t and connect each of the vertices in the set U to t by a directed edge entering t. Direct all the edges of the original graph to point from V to U. Assign 1 as the capacity of every edge in the network. A solution to the maximum-flow problem for the network yields a maximum matching for the original bipartite graph: it consists of the full edges (edges with the unit flow on them) between vertices of the original graph.

7.

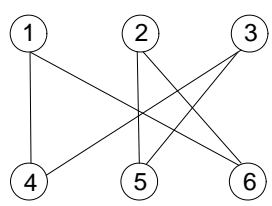

The greedy algorithm does not always find a maximum matching. As a counterexample, consider the bipartite graph shown below:

Since all its vertices have the same degree of 2, we can order them in numerical order of their labels: 1, 2, 3, 4, 5, 6. Using the same rule to break ties for selecting mates for vertices on the list, the greedy algorithm yields the matching $M = \{(1, 4), (2, 5)\}$, which is smaller than, say, $M^* = \{(1, 4), (2, 6), (3, 5)\}$.

8. A crucial observation is that for any edge between a leaf and its parent there is a maximum matching containing this edge. Indeed, consider a leaf v and its parent p. Let M be a maximum matching in the tree. If (v, p) is in M, we have a maximum matching desired. If M does not include (v, p), it must contain an edge (u, p) from some vertex $u \neq v$ to p because otherwise we could have added (v, p) to M to get a larger matching. But then simply replacing (u, p) by (v, p) in the matching M yields a maximum marching containing (v, p). This operation is to be repeated recursively for the smaller forest obtained.

   Based on this observation, Manber ([Man89], p. 431) suggested the following recursive algorithm. Take an arbitrary leaf v and match it to its parent.p. Remove from the tree both v and p along with all the edges incident to p. Also remove all the former sibling leaves of v, if any. This operation is to be repeated recursively for the smaller forest obtained.

   Thieling Chen [Thieling Chen, "Maximum Matching and Minimum Vertex Covers of Trees," *The Western Journal of Graduate Research*, vol. 10, no. 1, 2001, pp. 10-14] suggested to implement the same idea by processing vertices of the tree in the reverse BFS order (i.e., bottom up and right to left across each level) as in the following pseudocode:

   Algorithm *Tree-Max-Matching*
   //Constructs a maximum matching in a free tree
   //Input: A tree T
   //Output: A maximum cardinality matching M in T
   initialize matching M to the empty set
   starting at an arbitrary vertex, traverse T by BFS, numbering the visited vertices sequentially from 0 to $n-1$ and saving pointers to a visited vertex and its parent
   for $i \leftarrow n-1$ **downto** 0 **do**
       if vertex numbered i and its parent are both not marked
           add the edge between them to M
           mark the parent
   return M

   The time efficiency of this algorithm is obviously in $\Theta(n)$, where n is thenumber of vertices in an input tree.

10. No domino tiling of such a board is possible. Think of the board as being an 8×8 chessboard (with two missing squares at the diagonally opposite corners) whose squares of the board colored alternatingly black and white. Since a single domino would cover (match) exactly one black and one white square, no tiling of the board is possible because it has 32 squares of one color and 30 squares of the other color.

Exercises 10.4

1. Consider an instance of the stable marriage problem given by the following ranking matrix:

$$\begin{array}{cccc} & A & B & C \\ \alpha & 1,3 & 2,2 & 3,1 \\ \beta & 3,1 & 1,3 & 2,2 \\ \gamma & 2,2 & 3,1 & 1,3 \end{array}$$

   For each of its marriage matchings, indicate whether it is stable or not. For the unstable matchings, specify a blocking pair. For the stable matchings, indicate whether they are man-optimal, woman-optimal, or neither. (Assume that the Greek and Roman letters denote the men and women, respectively.)

2. Design a simple algorithm for checking whether a given marriage matching is stable and determine its time efficiency class.

3. Find a stable-marriage matching for the instance given in Problem 1 by applying the stable-marriage algorithm

   (a) in its men-proposing version.

   (b) in its women-proposing version.

4. Find a stable-marriage matching for the instance defined by the following ranking matrix:

$$\begin{array}{ccccc} & A & B & C & D \\ \alpha & 1,3 & 2,3 & 3,2 & 4,3 \\ \beta & 1,4 & 4,1 & 3,4 & 2,2 \\ \gamma & 2,2 & 1,4 & 3,3 & 4,1 \\ \delta & 4,1 & 2,2 & 3,1 & 1,4 \end{array}$$

5. Determine the time-efficiency class of the stable-marriage algorithm

   (a) in the worst case.

   (b) in the best case.

6. Prove that a man-optimal stable marriage set is always unique. Is it also true for a woman-optimal stable marriage matching?

7. Prove that in the man-optimal stable matching, each woman has the worst partner that she can have in any stable marriage matching.

8. Implement the stable-marriage algorithm given in Section 10.4 so that its running time is in $O(n^2)$. Run an experiment to ascertain its average-case efficiency.

9. Write a report on the ***college admission problem*** (residents-hospitals assignment) that generalizes the stable marriage problem in that a college can accept "proposals" from more than one applicant.

10. $\triangleright$ Consider the ***problem of the roommates***, which is related to but more difficult than the stable marriage problem: "An even number of boys wish to divide up into pairs of roommates. A set of pairings is called stable if under it there are no two boys who are not roommates and who prefer each other to their actual roommates." [Gal62] Give an instance of this problem that does *not* have a stable pairing.

Hints to Exercises 10.4

1. A marriage matching is obtained by selecting three matrix cells, one cell from each row and column. To determine the stability of a given marriage matching, check each of the remaining matrix cells for containing a blocking pair.

2. It suffices to consider each member of one sex (say, the men) as a potential member of a blocking pair.

3. An application of the men-proposing version to another instance is given in the section. For the women-proposing version, reverse the roles of the sexes.

4. You may use either the men-proposing or women-proposing version of the algorithm.

5. The time efficiency is clearly defined by the number of proposals made. You may but are not required to provide the exact number of proposals in the worst and best cases, respectively; an appropriate Θ class will suffice.

6. Prove it by contradiction.

7. Prove it by contradiction.

8. Choose data structures so that the innermost loop of the algorithm can run in constant time.

9. The principal references are [Gal62] and [Gus89].

10. Consider four boys, three of whom rate the fourth boy as the least desired roommate. Complete these rankings to obtain an instance with no stable pairing.

Solutions to Exercises 10.4

1. There are the total of $3! = 6$ one-one matchings of two disjoint 3-element sets:

	A	B	C
α	$\boxed{1,3}$	$2,2$	$3,1$
β	$3,1$	$\boxed{1,3}$	$2,2$
γ	$2,2$	$3,1$	$\boxed{1,3}$

$\{(\alpha, A), (\beta, B), (\gamma, C)\}$ is stable: no other cell can be blocking since each man has his best choice. This is obviously the man-optimal matching.

	A	B	C
α	$\boxed{1,3}$	$2,2$	$3,1$
β	$3,1$	$1,3$	$\boxed{2,2}$
γ	$2,2$	$\boxed{3,1}$	$1,3$

$\{(\alpha, A), (\beta, C), (\gamma, B)\}$ is unstable: (γ, A) is a blocking pair.

	A	B	C
α	$1,3$	$\boxed{2,2}$	$3,1$
β	$\boxed{3,1}$	$1,3$	$2,2$
γ	$2,2$	$3,1$	$\boxed{1,3}$

$\{(\alpha, B), (\beta, A), (\gamma, C)\}$ is unstable: (β, C) is a blocking pair.

	A	B	C
α	$1,3$	$\boxed{2,2}$	$3,1$
β	$3,1$	$1,3$	$\boxed{2,2}$
γ	$\boxed{2,2}$	$3,1$	$1,3$

$\{(\alpha, B), (\beta, C), (\gamma, A)\}$ is stable: all the other cells contain a 3 (the lowest rank) and hence cannot be a blocking pair. This is neither a man-optimal nor a woman-optimal matching since it's inferior to $\{(\alpha, A), (\beta, B), (\gamma, C)\}$ for the men and inferior to $\{(\alpha, C), (\beta, A), (\gamma, B)\}$ for the women.

	A	B	C
α	$1,3$	$2,2$	$\boxed{3,1}$
β	$\boxed{3,1}$	$1,3$	$2,2$
γ	$2,2$	$\boxed{3,1}$	$1,3$

$\{(\alpha, C), (\beta, A), (\gamma, B)\}$ is stable: no other cell can be blocking since each woman has her best choice. This is obviously the woman-optimal matching.

	A	B	C
α	$1,3$	$2,2$	$\boxed{3,1}$
β	$3,1$	$\boxed{1,3}$	$2,2$
γ	$\boxed{2,2}$	$3,1$	$1,3$

$\{(\alpha, C), (\beta, B), (\gamma, A)\}$ is unstable: (α, B) is a blocking pair.

2. **Stability-checking algorithm**
   Input: A marriage matching M of n (m, w) pairs along with rankings of the
   women by each man and rankings of the men by each woman
   Output: "yes" if the input is stable and a blocking pair otherwise
   for $m \leftarrow 1$ **to** n **do**
   for each w such that m prefers w to his mate in M **do**
   if w prefers m to her mate in M
   return (m, w)
   return "yes"

   With appropriate data structures, it is not difficult to implement this algorithm to run in $O(n^2)$ time. For example, the mates of the men and the mates of the women in a current matching can be stored in two arrays of size n and all the preferences can be stored in the $n \times n$ ranking matrix containing two rankings in each cell.

3. a.

Free men: α, β, γ

	A	B	C
α	$\boxed{1,3}$	$2,2$	$3,1$
β	$3,1$	$1,3$	$2,2$
γ	$2,2$	$3,1$	$1,3$

α proposed to A
A accepted

Free men: β, γ

	A	B	C
α	$\boxed{1,3}$	$2,2$	$3,1$
β	$3,1$	$\boxed{1,3}$	$2,2$
γ	$2,2$	$3,1$	$1,3$

β proposed to B
B accepted

Free men: γ

	A	B	C
α	$\boxed{1,3}$	$2,2$	$3,1$
β	$3,1$	$\boxed{1,3}$	$2,2$
γ	$2,2$	$3,1$	$\boxed{1,3}$

γ proposed to C
C accepted

The (man-optimal) stable marriage matching is $M = \{(\alpha, A), (\beta, B), (\gamma, C)\}$.

b.

Free women: A, B, C

	A	B	C
α	$1,3$	$2,2$	$3,1$
β	$\boxed{3,1}$	$1,3$	$2,2$
γ	$2,2$	$3,1$	$1,3$

A proposed to β
β accepted

Free women: B, C

	A	B	C
α	$1,3$	$2,2$	$3,1$
β	$\boxed{3,1}$	$1,3$	$2,2$
γ	$2,2$	$\boxed{3,1}$	$1,3$

B proposed to γ
γ accepted

Free women: C

	A	B	C
α	$1,3$	$2,2$	$\boxed{3,1}$
β	$\boxed{3,1}$	$1,3$	$2,2$
γ	$2,2$	$\boxed{3,1}$	$1,3$

C proposed to α
α accepted

The (woman-optimal) stable marriage matching is $M = \{(\beta, A), (\gamma, B), (\alpha, C)\}$.

4.

iteration 1

Free men: $\alpha, \beta, \gamma, \delta$

	A	B	C	D
α	$\boxed{1,3}$	$2,3$	$3,2$	$4,3$
β	$1,4$	$4,1$	$3,4$	$2,2$
γ	$2,2$	$1,4$	$3,3$	$4,1$
δ	$4,1$	$2,2$	$3,1$	$1,4$

α proposed to A; A accepted

iteration 2

Free men: β, γ, δ

	A	B	C	D
α	$\boxed{1,3}$	$2,3$	$3,2$	$4,3$
β	$\underline{1,4}$	$4,1$	$3,4$	$2,2$
γ	$2,2$	$1,4$	$3,3$	$4,1$
δ	$4,1$	$2,2$	$3,1$	$1,4$

β proposed to A; A rejected

iteration 3

Free men: β, γ, δ

	A	B	C	D
α	$\boxed{1,3}$	$2,3$	$3,2$	$4,3$
β	$1,4$	$4,1$	$3,4$	$\boxed{2,2}$
γ	$2,2$	$1,4$	$3,3$	$4,1$
δ	$4,1$	$2,2$	$3,1$	$1,4$

β proposed to D; D accepted

iteration 4

Free men: γ, δ

	A	B	C	D
α	$\boxed{1,3}$	$2,3$	$3,2$	$4,3$
β	$1,4$	$4,1$	$3,4$	$\boxed{2,2}$
γ	$2,2$	$\boxed{1,4}$	$3,3$	$4,1$
δ	$4,1$	$2,2$	$3,1$	$1,4$

γ proposed to B; B accepted

iteration 5

Free men: δ

	A	B	C	D
α	$\boxed{1,3}$	$2,3$	$3,2$	$4,3$
β	$1,4$	$4,1$	$3,4$	$\boxed{2,2}$
γ	$2,2$	$\boxed{1,4}$	$3,3$	$4,1$
δ	$4,1$	$2,2$	$3,1$	$\underline{1,4}$

δ proposed to D; D rejected

iteration 6

Free men: δ

	A	B	C	D
α	$\boxed{1,3}$	$2,3$	$3,2$	$4,3$
β	$1,4$	$4,1$	$3,4$	$\boxed{2,2}$
γ	$2,2$	$1,4$	$3,3$	$4,1$
δ	$4,1$	$\boxed{2,2}$	$3,1$	$1,4$

δ proposed to B; B replaced γ with δ

iteration 7

Free men: γ

	A	B	C	D
α	$1,3$	$2,3$	$3,2$	$4,3$
β	$1,4$	$4,1$	$3,4$	$\boxed{2,2}$
γ	$\boxed{2,2}$	$1,4$	$3,3$	$4,1$
δ	$4,1$	$\boxed{2,2}$	$3,1$	$1,4$

γ proposed to A; A replaced α with γ

iteration 8

Free men: α

	A	B	C	D
α	$1,3$	$\underline{2,3}$	$3,2$	$4,3$
β	$1,4$	$4,1$	$3,4$	$\boxed{2,2}$
γ	$\boxed{2,2}$	$1,4$	$3,3$	$4,1$
δ	$4,1$	$\boxed{2,2}$	$3,1$	$1,4$

α proposed to B; B rejected

iteration 9

Free men: α

	A	B	C	D
α	$1,3$	$2,3$	$\boxed{3,2}$	$4,3$
β	$1,4$	$4,1$	$3,4$	$\boxed{2,2}$
γ	$\boxed{2,2}$	$1,4$	$3,3$	$4,1$
δ	$4,1$	$\boxed{2,2}$	$3,1$	$1,4$

α proposed to C; C accepted

Free men: none

$M = \{(\alpha, C), (\beta, D), (\gamma, A), (\delta, B)\}$

5. a. The worst-case time efficiency of the algorithm is $\Theta(n^2)$. On the one hand, the total number of the proposals, $P(n)$, cannot exceed n^2, the total number of possible partners for n men, because a man does not propose to the same woman more than once. On the other hand, for the instance of size n where all the men and women have the identical preference list 1, 2, ..., n, $P(n) = \sum_{i=1}^{n} i = n(n+1)/2$. Thus, if $P_w(n)$ is the number of proposals made by the algorithm in the worst case,

$$n(n+1)/2 \leq P_w(n) \leq n^2,$$

i.e., $P_w(n) \in \Theta(n^2)$.

b. The best-case time efficiency of the algorithm is $\Theta(n)$: the algorithm makes the minimum of n proposals, one by each man, on the input that ranks first a different woman for each of the n men.

6. Assume that there are two distinct man-optimal solutions to an instance of the stable marriage problem. Then there must exist at least one man m matched to two different women w_1 and w_2 in these solutions. Since no ties are allowed in the rankings, m must prefer one of these two women to the other, say, w_1 to w_2. But then the marriage matching in which m is matched with w_2 is not man-optimal in contradiction to the assumption.

   Of course, a woman-optimal solution is unique too due to the complete symmetry of these notions.

7. Assume that on the contrary there exists a man-optimal stable matching M in which some woman w doesn't have the worst possible partner in a stable matching, i.e., w prefers her partner m in M to her partner $\bar{m}$ in another stable matching $\bar{M}$. Since $(m, w) \notin \bar{M}$, m must prefer his partner $\bar{w}$ in $\bar{M}$ to w because otherwise (m, w) would be a blocking pair for $\bar{M}$. But this contradicts the assumption that M is a man-optimal stable matching in which every man, including m, has the best possible partner in a stable matching.

8. n/a

9. n/a

10. Consider an instance of the problem of the roommates with four boys α, β, γ, and δ and the following preference lists ($*$ stands for any legitimate

rating):

boy	rank 1	rank 2	rank 3
α	β	γ	δ
β	γ	α	δ
γ	α	β	δ
δ	$*$	$*$	$*$

Any pairing would have to pair one of the boys α, β, γ with δ. But any such pairing would be unstable since whoever is paired with δ will want to move out and one of the other two boys, having him rated first, will prefer him to his current roommate. For example, if α is paired with δ then β and γ are paired too while γ prefers α to β (in addition to α preferring γ to δ).

Note: This example is from the seminal paper by D. Gale and L. S. Shapley "College Admissions and the Stability of Marriage", *American Mathematical Monthly*, vol. 69 (Jan. 1962), 9-15. For an in-depth discussion of the problem of the roommates see the monograph by D. Gusfield and R.W. Irwing *The Stable Marriage Problem*: *Structure and Algorithms,*. MIT Press, 1989.

This file contains the exercises, hints, and solutions for Chapter 11 of the book "Introduction to the Design and Analysis of Algorithms," 3rd edition, by A. Levitin. The problems that might be challenging for at least some students are marked by $\triangleright$; those that might be difficult for a majority of students are marked by $\blacktriangleright$.

Exercises 11.1

1. Prove that any algorithm solving the alternating-disk puzzle (Problem 14 in Exercises 3.1) must make at least $n(n+1)/2$ moves to solve it. Is this lower bound tight?

2. Prove that the classic recursive algorithm for the Tower of Hanoi problem (Section 2.4) makes the minimum number of disk moves needed to solve the problem.

3. Find a trivial lower-bound class for each of the following problems and indicate, if you can, whether this bound is tight.

   a. Finding the largest element in an array

   b. Checking completeness of a graph represented by its adjacency matrix

   c. Generating all the subsets of a n-element set

   d. Determining whether n given real numbers are all distinct

4. Consider the problem of identifying a lighter fake coin among n identical-looking coins with the help of a balance scale. Can we use the same information-theoretic argument as the one in the text for the number of questions in the guessing game to conclude that any algorithm for identifying the fake will need at least $\lceil \log_2 n \rceil$ weighings in the worst case?

5. Prove that any comparison-based algorithm for finding the largest element of an n-element set of numbers must make $n-1$ comparisons in the worst case.

6. Find a tight lower bound for sorting an array by exchanging its adjacent elements.

7. $\triangleright$ Give an adversary argument proof that the time efficiency of any algorithm that checks connectivity of a graph with n vertices is in $\Omega(n^2)$, provided the only operation allowed for an algorithm is to inquire about the presence of an edge between two vertices of the graph. Is this lower bound tight?

8. What is the minimum number of comparisons needed for a comparison-based sorting algorithm to merge any two sorted lists of sizes n and $n+1$ elements, respectively? Prove the validity of your answer.

9. Find the product of matrices A and B through a transformation to a product of two symmetric matrices if

$$A = \begin{bmatrix} 1 & -1 \\ 2 & 3 \end{bmatrix} \text{ and } B = \begin{bmatrix} 0 & 1 \\ -1 & 2 \end{bmatrix}.$$

10. a. Can one use this section's formulas that indicate the complexity equivalence of multiplication and squaring of integers to show the complexity equivalence of multiplication and squaring of square matrices?

    b. Show that multiplication of two matrices of order n can be reduced to squaring a matrix of order $2n$.

11. Find a tight lower bound class for the problem of finding two closest numbers among n real numbers x_1, x_2, ..., x_n.

12. Find a tight lower-bound class for the number placement problem (Problem 9 in Exercises 6.1).

Hints to Exercises 11.1

1. Is it possible to solve the puzzle by making fewer moves than the brute-force algorithm? Why?

2. Since you know that the number of disk moves made by the classic algorithm is $2^n - 1$, you can simply prove (e.g., by mathematical induction) that for any algorithm solving this problem the number of disk moves $M(n)$ made by the algorithm is greater than or equal to $2^n - 1$. Alternatively, you can show that if $M^*(n)$ is the minimum needed number of disk moves then $M^*(n)$ satisfies the recurrence relation

$$M^*(n) = 2M^*(n-1) + 1 \text{ for } n > 1 \text{ and } M^*(1) = 1,$$

   whose solution is $2^n - 1$.

3. All these questions have straightforward answers. If a trivial lower bound is tight, don't forget to mention a specific algorithm that proves its tightness.

4. Reviewing Section 4.4, where the fake-coin problem was introduced, should help in answering the question.

5. Pay attention to comparison losers.

6. Think inversions.

7. Divide the set of vertices of an input graph into two disjoints subsets U and W having $\lfloor n/2 \rfloor$ and $\lceil n/2 \rceil$ vertices respectively and show that any algorithm will have to check for an edge between every pair of vertices (u, w), where $u \in U$ and $w \in W$, before the graph's connectivity can be established.

8. The question and the answer are quite similar to the case of two n-element sorted lists discussed in the section. So is the proof of the lower bound.

9. Simply follow the transformation formula suggested in the section.

10. a. Check whether the formulas hold for two arbitrary square matrices.

    b. Use a formula similar to the one showing that multiplication of arbitrary square matrices can be reduced to multiplication of symmetric matrices.

11. What problem with a known lower bound is most similar to the one in question? After finding an appropriate reduction, do not forget to indicate an algorithm that makes the lower bound tight.

12. Use the problem reduction method.

Solutions to Exercises 11.1

1. In the initial position of the puzzle, the ith light disk has exactly i dark disks to the left of it ($i = 1, 2, ..., n$). Hence the total number of the dark disks that are to the left of the light disks is initially equal to $\sum_{i=1}^{n} i = n(n+1)/2$. There are no dark disks to the left of a light disk in the final state of the puzzle. Since one move can only swap two neighboring disks—and hence decrease the total number of dark disks to the left of a light disk by one—the puzzle requires at least $n(n+1)/2$ moves to be solved. This bound is tight because the brute-force algorithm (see the solution to Problem 14 in Exercises 3.1) makes exactly this number of moves.

2. Let $M(n)$ be the number of disk moves made by some algorithm solving the Tower of Hanoi problem. We'll prove by induction that

$$M(n) \geq 2^n - 1 \text{ for } n \geq 1.$$

For the basis case of $n = 1$, $M(1) \geq 2^1 - 1$ holds. Assume now that the inequality holds for $n \geq 1$ disks and consider the case of $n+1$ disks. Before the largest disk can be moved, all n smaller disks must be in a tower on another peg. By the inductive assumption, it will require at least $2^n - 1$ disk moves. Moving the largest disk to the destination peg will take at least 1 move. After the largest disk is moved on the destination peg for the last time, the n smaller disks will have to be moved from its tower formation on top of the largest disk, which will require at least $2^n - 1$ moves by the inductive assumption. Therefore:

$$M(n+1) \geq (2^n - 1) + 1 + (2^n - 1) = 2^{n+1} - 1.$$

The alternative proof via setting a recurrence for the minimum number of moves $M^*(n)$ follows essentially the same logic as the proof above.

3. a. All n elements of a given array need to be processed to find its largest element (otherwise, if an unprocessed element is larger than all the others, the output cannot be correct) and just one item needs to be produced (if just the value of the largest element or a position of the largest element needs to be returned). Hence the trivial lower bound is linear. It is tight because the standard one-pass algorithm for this problem is in $\Theta(n)$.

   b. Since the existence of an edge between all $n(n-1)/2$ pairs of vertices needs to be verified in the worst case before establishing completeness of a graph with n vertices, the trivial lower bound is quadratic. It is tight because this is the amount of work done by the brute-force algorithm that simply checks all the elements in the upper-triangular part of the matrix until either a zero is encountered or no unchecked elements are left.

c. The size of the problem's output is 2^n. Hence, the lower bound is exponential. The bound is tight because efficient algorithms for subset generation (Section 4.3) spend a constant time on each of them (except, possibly, for the first one).

d. The size of the problem's input is n while the output is just one bit. Hence, the trivial lower bound is linear. It is not tight: according to the known result quoted in the section, the tight lower bound for this problem is $n \log n$.

4. The answer is no. The problem can be solved with fewer weighings by dividing the coins into three rather than two subsets with about the same number of coins each. The information-theoretic argument, if used, has to take into account the fact that one weighing reduces uncertainty more than for the number-guessing problem because it can have three rather than two outcomes.

5. Every comparison of two (distinct) elements produces one "winner" and one "loser". If less than $n-1$ comparisons are made, at least two elements will be with no losses. Hence, it would be impossible to say which of them is the largest element.

6. Recall that an inversion in an array is any pair of its elements that are out of order, i.e., $A[i] > A[j]$ while $i < j$. The maximum number of inversions in an n-element array is attained when its elements are strictly decreasing; this maximum is equal to $\sum_{i=2}^{n}(i-1) = (n-1)n/2$. Since a swap of two adjacent elements can decrease the total number of inversions only by one, the worst-case number of such swaps required for sorting an n-element array will be equal to $(n-1)n/2$ as well. This bound is tight because it is attained by both bubble sort and insertion sort.

7. Consider the following rule for the adversary to follow: Divide the set of vertices of an input graph into two disjoints subsets U and W having $\lfloor n/2 \rfloor$ and $\lceil n/2 \rceil$ vertices respectively (e.g., by putting the first $\lfloor n/2 \rfloor$ vertices into U and the remaining $\lceil n/2 \rceil$ vertices into W). Whenever an algorithm inquires about an edge between two vertices, reply yes if and only if both vertices belong to either U or to W. If the algorithm stops before inquiring about a pair of vertices (u, v), where $u \in U$ and $w \in W$, with the positive answer about the graph's connectivity, present the disconnected graph with all possible edges between vertices in U, all possible edges between vertices in W, and no edges between vertices of U and W, including u and w. If the algorithm stops before inquiring about a pair of vertices (u, w), where $u \in U$ and $w \in W$, with the negative answer

about the graph's connectivity, present the connected graph with all possible edges between vertices in U, all possible edges between vertices in W, and the edge between u and w. Hence, any correct algorithm must inquire about at least $\lfloor n/2 \rfloor \cdot \lceil n/2 \rceil \in \Omega(n^2)$ possible edges in the worst case.

The quadratic lower bound is tight because a depth-first search traversal solves the problem in $O(n^2)$ time.

Note: In fact, all $n(n-1)/2$ potential edges need to be checked in the worst case (see [Bra96, Sec. 12.3.2]).

8. Any comparison-based algorithm will need at least $2n$ comparisons to merge two arbitrary sorted lists of sizes n and $n+1$, respectively. The proof is obtained via the adversary argument similar to the one given in the section for the case of two n-element lists.

9. For $A = \begin{bmatrix} 1 & -1 \\ 2 & 3 \end{bmatrix}$ and $B = \begin{bmatrix} 0 & 1 \\ -1 & 2 \end{bmatrix}$, the respective transposes are

$$A^T = \begin{bmatrix} 1 & 2 \\ -1 & 3 \end{bmatrix} \text{ and } B^T = \begin{bmatrix} 0 & -1 \\ 1 & 2 \end{bmatrix}.$$

Hence, $X = \begin{bmatrix} 0 & A \\ A^T & 0 \end{bmatrix}$ and $Y = \begin{bmatrix} 0 & B^T \\ B & 0 \end{bmatrix}$ are, respectively,

$$X = \begin{bmatrix} 0 & 0 & 1 & -1 \\ 0 & 0 & 2 & 3 \\ 1 & 2 & 0 & 0 \\ -1 & 3 & 0 & 0 \end{bmatrix} \text{ and } Y = \begin{bmatrix} 0 & 0 & 0 & -1 \\ 0 & 0 & 1 & 2 \\ 0 & 1 & 0 & 0 \\ -1 & 2 & 0 & 0 \end{bmatrix}.$$

Thus,

$$XY = \begin{bmatrix} 0 & 0 & 1 & -1 \\ 0 & 0 & 2 & 3 \\ 1 & 2 & 0 & 0 \\ -1 & 3 & 0 & 0 \end{bmatrix} \begin{bmatrix} 0 & 0 & 0 & -1 \\ 0 & 0 & 1 & 2 \\ 0 & 1 & 0 & 0 \\ -1 & 2 & 0 & 0 \end{bmatrix} = \begin{bmatrix} 1 & -1 & 0 & 0 \\ -3 & 8 & 0 & 0 \\ 0 & 0 & 2 & 3 \\ 0 & 0 & 3 & 7 \end{bmatrix},$$

with the product AB produced in the upper left quadrant of XY.

10. a. The formula $XY = \frac{1}{4}[(X+Y)^2 - (X-Y)^2]$ does not hold for arbitrary square matrices because it relies on commutativity of multiplication (i.e., $XY = YX$):

$$\begin{aligned} \frac{1}{4}[(X+Y)^2 - (X-Y)^2] &= \frac{1}{4}[(X+Y)(X+Y) - (X-Y)(X-Y)] \\ &= \frac{1}{4}[2XY + 2YX] = \frac{1}{2}[XY + YX] \neq XY. \end{aligned}$$

b. The problem is solved by the following reduction formula

$$\begin{bmatrix} 0 & A \\ B & 0 \end{bmatrix}^2 = \begin{bmatrix} AB & 0 \\ 0 & BA \end{bmatrix},$$

which allows us to obtain products AB and BA as a result of matrix squaring.

11. The element uniqueness problem can be reduced to the closest numbers problem. (After solving the latter, it suffices to check whether the distance between the closest numbers is zero to solve the former.) This implies that $\Omega(n \log n)$, the lower bound for the element uniqueness problem, is also a lower bound for the closest numbers problem. The presorting-based algorithm (see Example 1 in Section 6.1)—with an $n \log n$ sorting method such as mergesort—makes this lower bound tight for the closest numbers problem as well.

12. Sorting a list of numbers is a special case of the number placement problem. This implies that $\Omega(n \log n)$, the lower bound for sorting, is also a lower bound for the number placement problem. The presorting-based algorithm for the latter (see the solution to Problem 9 in Exercises 6.1)—with an $n \log n$ sorting method such as mergesort or heapsort— makes this lower bound tight for the number placement problem as well.

Exercises 11.2

1. Prove by mathematical induction that

   a. $h \geq \lceil \log_2 l \rceil$ for any binary tree with height h and the number of leaves l.

   b. $h \geq \lceil \log_3 l \rceil$ for any ternary tree with height h and the number of leaves l.

2. Consider the problem of finding the median of a three-element set $\{a, b, c\}$ of orderable items.

   a. What is the information-theoretic lower bound for comparison-based algorithms solving this problem?

   b. Draw a decision tree for an algorithm solving this problem.

   c. If the worst-case number of comparisons in your algorithm is greater than the information-theoretic lower bound, do you think an algorithm matching the lower bound exists? (Either find such an algorithm or prove its impossibility).

3. Draw a decision tree and find the number of key comparisons in the worst and average cases for

   a. the three-element basic bubble sort.

   b. the three-element enhanced bubble sort (which stops if no swaps have been made on its last pass).

4. Design a comparison-based algorithm for sorting a four-element array with the smallest number of element comparisons possible.

5. ► Design a comparison-based algorithm for sorting a five-element array with seven comparisons in the worst case.

6. Draw a binary decision tree for searching a four-element ordered list by sequential search.

7. ▷ Compare the two lower bounds for searching a sorted array—$\lceil \log_3(2n+1) \rceil$ and $\lceil \log_2(n+1) \rceil$—to show that

   a. $\lceil \log_3(2n+1) \rceil \leq \lceil \log_2(n+1) \rceil$ for every positive integer n.

   b. $\lceil \log_3(2n+1) \rceil < \lceil \log_2(n+1) \rceil$ for every positive integer $n \geq n_0$.

8. What is the information-theoretic lower bound for finding the maximum of n numbers by comparison-based algorithms? Is this bound tight?

9. A ***tournament tree*** is a complete binary tree reflecting results of a "knockout tournament": its leaves represent n players entering the tournament, and each internal node represents a winner of a match played by the players represented by the node's children. Hence, the winner of the tournament is represented by the root of the tree.

   a. What is the total number of games played in such a tournament?

   b. How many rounds are there in such a tournament?

   c. Design an efficient algorithm to determine the second best player using the information produced by the tournament. How many extra games does your algorithm require?

10. *Advanced fake-coin problem* There are $n \geq 3$ coins identical in appearance; either all are genuine or exactly one of them is fake. It is unknown whether the fake coin is lighter or heavier than the genuine one. You have a balance scale with which you can compare any two sets of coins. That is, by tipping to the left, to the right, or staying even, the balance scale will tell whether the sets weigh the same or which of the sets is heavier than the other, but not by how much. The problem is to find whether all the coins are genuine and, if not, to find the fake coin and establish whether it is lighter or heavier then the genuine ones.

    a. Prove that any algorithm for this problem must make at least $\lceil \log_3(2n+1) \rceil$ weighings in the worst case.

    b. Draw a decision tree for an algorithm that solves the problem for $n = 3$ coins in two weighings.

    c. Prove that there exists no algorithm that solves the problem for $n = 4$ coins in two weighings.

    d. Draw a decision tree of an algorithm that solves the problem for $n = 4$ coins in two weighings by using an extra coin known to be genuine.

    e.▶ Draw a decision tree that solves the classic version of the problem—that for $n = 12$ coins in three weighings (with no extra coins being used).

11. *Jigsaw puzzle* A jigsaw puzzle contains n pieces. A "section" of the puzzle is a set of one or more pieces that have been connected to each other. A "move" consists of connecting two sections. What algorithm will minimize the number of moves required to complete the puzzle?

Hints to Exercises 11.2

1. a. Prove first that $2^h \geq l$ by induction on h.

   b. Prove first that $3^h \geq l$ by induction on h.

2. a. How many outcomes does the problem have?

   b. Of course, there are many ways to solve this simple problem.

   c. Thinking about a, b, and c as points on the real line should help.

3. This is a straightforward question. You may assume that three elements to be sorted are distinct. (If you need help, see decision trees for the three-element selection sort and three-element insertion sort in the section).

4. Compute a nontrivial lower bound for sorting a four-element array and then identify a sorting algorithm whose number of comparisons in the worst case matches the lower bound.

5. This is not an easy task. None of the standard sorting algorithms can do this. Try to design a special algorithm that squeezes as much information as possible from each of its comparisons.

6. This is a very straightforward question. Use the obvious observation that sequential search in a sorted array can be stopped as soon as an element larger than the search key is encountered.

7. a. Start by transforming the logarithms to the same base.

   b. The easiest way is to prove that

$$\lim_{n\to\infty} \frac{\lceil \log_2(n+1) \rceil}{\lceil \log_3(2n+1) \rceil} > 1.$$

   To get rid of the ceiling functions, you can use

$$\frac{f(n)-1}{g(n)+1} < \frac{\lceil f(n) \rceil}{\lceil g(n) \rceil} < \frac{f(n)+1}{g(n)-1}$$

   where $f(n) = \log_2(n+1)$ and $g(n) = \log_3(2n+1)$ and show that

$$\lim_{n\to\infty} \frac{f(n)-1}{g(n)+1} = \lim_{n\to\infty} \frac{f(n)+1}{g(n)-1} > 1.$$

8. The answer to the first question follows directly from inequality (11.1). The answer to the second is no (why?).

9. a. Think losers.

   b. Think the height of the tournament tree or, alternatively, the number of steps needed to reduce an n-element set to a one-element set by halving.

   c. After the winner has been determined, which player can be the second best?

10. a. How many outcomes does this problem have?

    b. Draw a ternary decision tree that solves the problem.

    c. Show that each of the two cases—weighing two coins (one on each cup of the scale) or four coins (two on each cup of the scale)—yields at least one situation with more than three outcomes still possible. The latter cannot be resolved uniquely with a single weighing.[1]

    d. Decide first whether you should start with weighing two coins. Do not forget that you can take advantage of the extra coin known to be genuine.

    e. This is a famous puzzle. The principal insight is that of the solution to part d.

11. If you want to solve the problem in the spirit of the section, represent a process of assembling the puzzle by a binary tree.

[1] This approach of using an information-theoretic reasoning for the problem was suggested by Brassard and Bratley [BB96].

Solutions to Exercises 11.2

1. a. We'll prove by induction on h that that $2^h \geq l$ for any nonempty binary tree with height $h \geq 0$ and the number of leaves l. For the basis case of $h = 0$, we have $2^0 \geq 1$. For the general case, assume that $2^h \geq l$ holds for any binary tree whose height doesn't exceed h. Consider an arbitrary binary tree T of height $h+1$; let T_L and T_R be its left and right subtrees, respectively. (One of T_L and T_R, but not both of them, can be empty.) The heights of T_L and T_R cannot exceed h, and the number of leaves in T is equal to the number of leaves in T_L and T_R. Whether or not T_L is empty, $l(T_L) \leq 2^h$. Indeed, if it's not empty, it is true by the inductive assumption; if it is empty, $l(T_L) = 0$ and therefore smaller than 2^h. By the same reasons, $l(T_R) \leq 2^h$. Hence, we obtain the following inequality for the number of leaves $l(T)$ in T:

$$l(T) = l(T_L) + l(T_R) \leq 2^h + 2^h = 2^{h+1}.$$

Taking binary logarithms of both hand sides of the proved inequality $l \leq 2^h$ yields $\log_2 l \leq h$ and, since h is an integer, $h \geq \lceil \log_2 l \rceil$.

b. The proof is analogous to the one given for part a.

2. a. Since the problem has three possible outcomes, the information-theoretic lower bound is $\lceil \log_2 3 \rceil = 2$.

b.

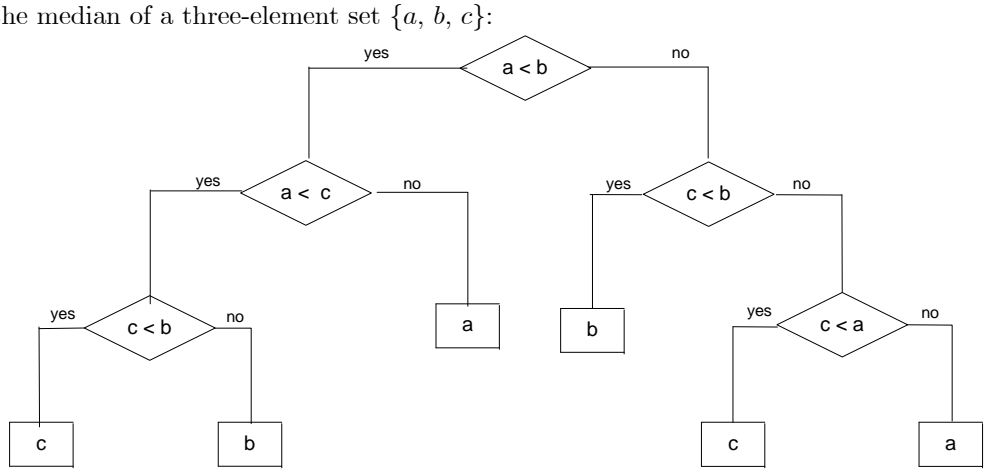

Here is a decision tree for an algorithm for the problem of finding the median of a three-element set $\{a, b, c\}$:

Note: The problem can also be solved by sorting a, b, c by one of the sorting algorithms.

c. It is impossible to find the median of three arbitrary real numbers in less than three comparisons (with a comparison-based algorithm). The first comparison will establish endpoints of some interval. The second

comparison (unless it's the same as the first one) will compare the third number with one of these endpoints. If that third number is compared to the left end of the interval and it is larger than it, it would be impossible to say without one more comparison whether this number or the right endpoint is the median. Similarly, if the third number is compared with the right end of the interval and it is smaller than it, it would be impossible to say without one more comparison whether this number or the left endpoint is the median. (This proof can be rephrased as an adversary argument.)

Note: As mentioned in Section 11.1, the following lower bound is known for comparison-based algorithms for finding the median of an n-element set (see, e.g., [Baa00, p.240]):

$$C_w(n) \geq \frac{3}{2}(n-1) \quad \text{for odd } n.$$

3. a.

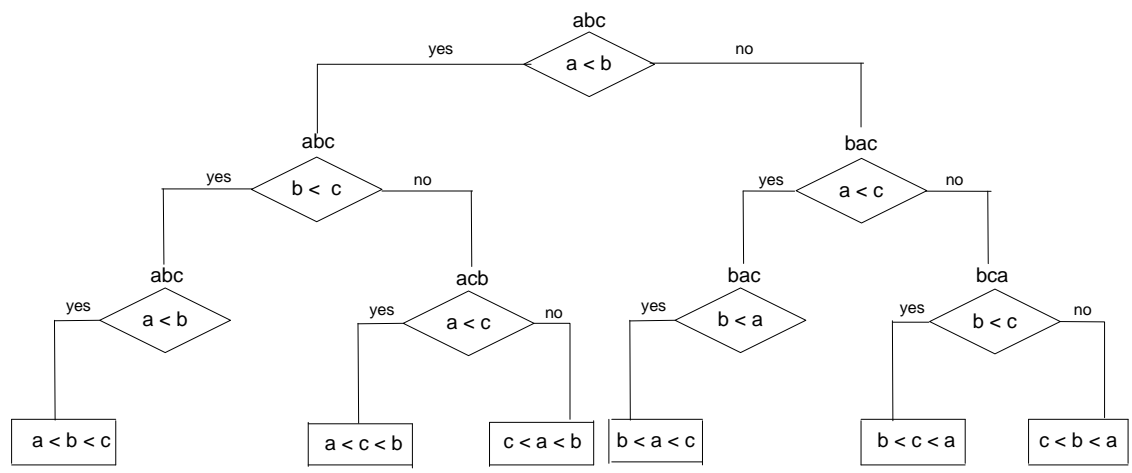

Here is a decision tree for sorting an array of three distinct elements a, b, and c by basic bubble sort:

The algorithm makes exactly three comparisons on any of its inputs.

b.

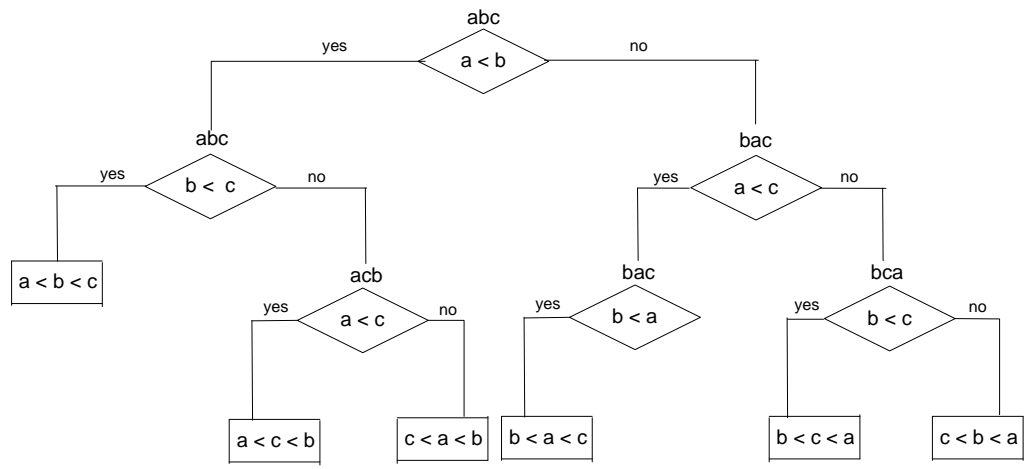

Here is a decision tree for sorting an array of three distinct elements by enhanced bubble sort:

The algorithm makes three comparisons in the worst case and $(2+3+3+3+3+3)/6 = 2\frac{5}{6}$ comparisons in the average case.

4. $\lceil \log_2 4! \rceil = 5$. Mergesort (as described in Section 5.1) sorts any four-element array with no more than five comparisons: two comparisons are made to sort the two halves and no more than three comparisons are needed to merge them.

5. The following solution is presented by Knuth [KnuIII, pp. 183–184]. Let a, b, c, d, e be five distinct elements to be sorted. First, we compare a with b and c with d. Without loss of generality we can assume that $a < b$ and $c < d$. This can be depicted by the following digraph of five vertices, in which a path indicates an ordered subsequence:

$$\begin{array}{ccc} b & d & \\ \uparrow & \uparrow & \\ a & c & e \end{array}$$

Then we compare the larger elements of the two pairs; without loss of generality, we can assume that $b < d$:

$$\begin{array}{ccccc} b & \rightarrow & d & & \\ \uparrow & & \uparrow & & \\ a & & c & & e \end{array}$$

So far, we performed 3 comparisons. Now, we insert e in its appropriate position in the ordered subsequence $a < b < d$; it can be done in 2 comparisons if we start by comparing e with b. This results in one of the four

following situations:

$$\begin{array}{cccccccc} e \to a \to b \to d & & a \to e \to b \to d & & a \to b \to e \to d & & a \to b \to d & \to e \\ \uparrow & & \uparrow & & \uparrow & & \uparrow & \\ c & & c & & c & & c & \end{array}$$

What remains to be done is to insert c in its appropriate position. Taking into account the information that $c < d$, it can be done in 2 comparisons in each of the four cases depicted above. (For example, for the first case, compare c with a and then, depending on the result, with either e or b.)

6.

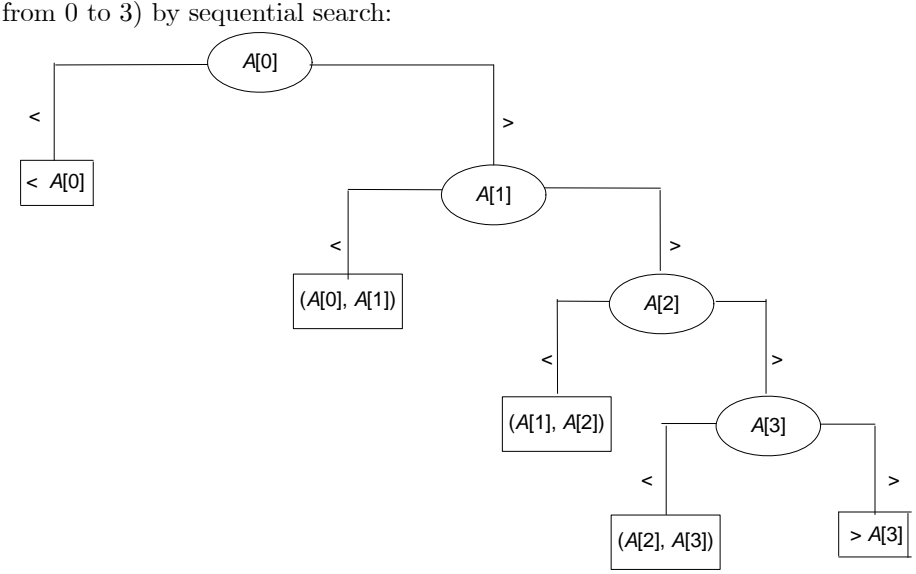

Here is a decision tree for searching a four-element ordered list (indexed from 0 to 3) by sequential search:

7. a. Since $a \le b$ implies $\lceil a \rceil \le \lceil b \rceil$ (because $a \le b \le \lceil b \rceil$, and therefore, since $\lceil b \rceil$ is an integer, $\lceil a \rceil \le \lceil b \rceil$ by the definition of $\lceil a \rceil$), it will suffice to show that

$$\log_3(2n+1) \le \log_2(n+1) \text{ for every } n \ge 1.$$

Using elementary properties of logarithms, we obtain the following chain of equivalent inequalities:

$$\begin{aligned} \frac{\log_2(2n+1)}{\log_2 3} &\le \log_2(n+1) \\ \log_2(2n+1) &\le \log_2 3 \log_2(n+1) \\ \log_2(2n+1) &\le \log_2(n+1)^{\log_2 3} \end{aligned}$$

$$(2n+1) \le (n+1)^{\log_2 3}.$$

One way to prove that the last inequality holds for every $n \geq 1$ is to consider the function

$$f(x) = (x+1)^{\log_2 3} - (2x+1)$$

and verify that $f(1) = 2^{\log_2 3} - 3 = 0$ and $f'(1) = \log_2 3(1+1)^{\log_2 3 - 1} - 2 = \log_2 3 \cdot 2^{\log_2(3/2)} - 2 = \log_2 3 \cdot (3/2) - 2 > 0$.

b. The easiest way is to prove a stronger assertion:

$$\lim_{n\to\infty} \frac{\lceil \log_2(n+1) \rceil}{\lceil \log_3(2n+1) \rceil} > 1,$$

which implies that

$$\frac{\lceil \log_2(n+1) \rceil}{\lceil \log_3(2n+1) \rceil} > 1 \quad \text{for every } n \geq n_0.$$

To get rid of the ceiling functions, we can use

$$\frac{f(n)-1}{g(n)+1} < \frac{\lceil f(n) \rceil}{\lceil g(n) \rceil} < \frac{f(n)+1}{g(n)-1}$$

where $f(n) = \log_2(n+1)$ and $g(n) = \log_3(2n+1)$ for $n > 1$ and show that

$$\lim_{n\to\infty} \frac{f(n)-1}{g(n)+1} = \lim_{n\to\infty} \frac{f(n)+1}{g(n)-1} > 1.$$

Indeed, using l'Hôpital's Rule, we obtain the following:

$$\begin{aligned} \lim_{n\to\infty} \frac{f(n)-1}{g(n)+1} &= \lim_{n\to\infty} \frac{\log_2(n+1)-1}{\log_3(2n+1)+1} \\ &= \lim_{n\to\infty} \frac{\frac{1}{n+1} \cdot \frac{1}{\ln 2}}{\frac{1}{2n+1} \cdot \frac{2}{\ln 3}} = \frac{\ln 3}{\ln 2} = \log_2 3. \end{aligned}$$

Computing the limit of $\frac{f(n)+1}{g(n)-1}$ in the exactly same way yields the same result. Therefore, according to a well-known theorem of calculus,

$$\lim_{n\to\infty} \frac{\lceil f(n) \rceil}{\lceil g(n) \rceil} = \lim_{n\to\infty} \frac{\lceil \log_2(n+1) \rceil}{\lceil \log_3(2n+1) \rceil} = \log_2 3 > 1,$$

and hence there exists n_0 such that

$$\frac{\lceil \log_2(n+1) \rceil}{\lceil \log_3(2n+1) \rceil} > 1 \text{ for every } n \geq n_0.$$

8. Since any of the n numbers can be the maximum, the number of leaves in a decision tree of any algorithm solving the problem will be at least n. Hence, according to inequality (11.1), the lower bound for the number of comparisons made by any comparison-based algorithm in the worst case is $\lceil \log_2 n \rceil$. This bound is not tight. At least $n-1$ comparisons are needed because at least $n-1$ numbers should "lose" their comparions before the maximum is found.

9. a. Before a winner can be determined, $n-1$ players must lose a game. Since each game results in one loser, $n-1$ games are played in a single-elimination tournament with n players.

   b. The tournament tree has n leaves (the number of players) and $n-1$ internal nodes (the number of games—see part a). Hence the total number of nodes in this binary tree is $2n-1$, and, since it is complete, its height h is equal to

   $$h = \lfloor \log_2(2n-1) \rfloor = \lceil \log_2(2n-1+1) \rceil - 1 = \lceil \log_2 2 + \log_2 n \rceil - 1 = \lceil \log_2 n \rceil.$$

   Alternatively, one can solve the recurrence relation for the number of rounds

   $$R(n) = R(\lceil n/2 \rceil) + 1 \quad \text{for } n > 1, \quad R(1) = 0,$$

   to obtain $R(n) = \lceil \log_2 n \rceil$.

   c. The second best player can be any player who lost to the winner and nobody else. These players can be made play their own knock-out tournament by following the path from the leaf representing the winner to the root and assuming that the winner lost the first match. This will require no more than $\lceil \log_2 n \rceil - 1 = \lfloor \log_2(n-1) \rfloor$ games.

10. a. Since each of the n coins can be either lighter or heavier than all the others and all the coins can be genuine, the total number of possible outcomes is $2n+1$. Since each weighing can have three results, the smallest number of weighings must be at least $\lceil \log_3(2n+1) \rceil$.

    b.

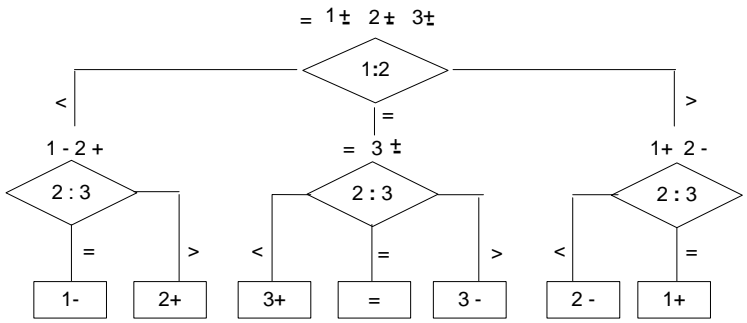

In the decision tree below, the coins are numbered from 1 to 3. Internal nodes indicate weighings, with the coins being weighted listed inside the node. (E.g., the root corresponds to the first weighing in which coin 1 and 2 are put on the left and right cup of the scale, respectively). Edges to a node's children are marked according to the node's weighing outcome: $<$ means that the left cup's weight is smaller than that of the right's cup; $=$ means that the weights are equal; $>$ means that the left cup's weight is larger than that of the right cup. Leaves indicate final outcomes: $=$ means that all the coins are genuine, a particular coin followed by $+$ or $-$

means this coins is heavier or lighter, respectively. A list above an internal node indicates the outcomes that are still possible before the weighing indicated inside the node. For example, before coins 1 and 2 are put on the left and right cups, respectively, in the first weighing of the algorithm, the list = 1± 2± 3± indicates that either all the coins are genuine (=), or coin 1 is either heavier or lighter (1±) or coin 2 is either heavier or lighter (2±) or coin 3 is either heavier or lighter (3±).

c. There are two reasonable possibilities for the first weighing: to weigh two coins (i.e., one on each cup of the scale) and to weigh four coins (i.e., two on each cup). If an algorithm weighs two coins and they weigh the same, five outcomes remain possible for the two other coins. If an algorithm weighs four coins and they don't weigh the same, four outcomes remain possible. Since more than three possible outcomes cannot be resolved by one weighing, no algorithm will be able to solve the puzzle with the total of two weighings.

d.

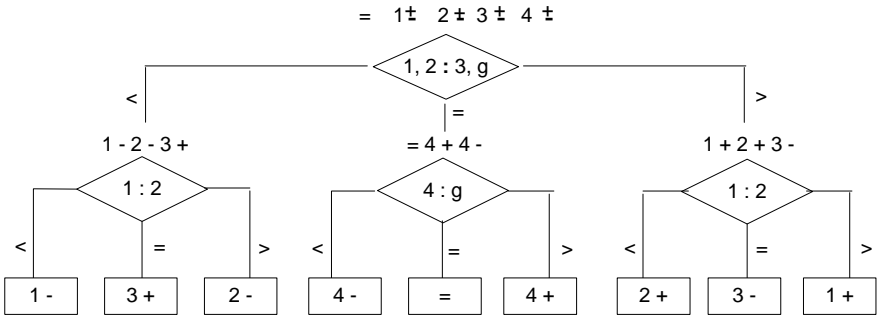

Here is a decision three of an algorithm that solves the fake-coin puzzle for $n = 4$ in two weighings by using an extra coin (denoted g) known to be genuine:

(The coins are assumed to be numbered form 1 to 4. All possible outcomes before a weighing are listed above the weighing's diamond box. A

plus or minus next to a coin's number means that the coin is heavier or lighter than the genuine one, respectively; the equality sign in the leaf means that all the coins are genuine.)

e.

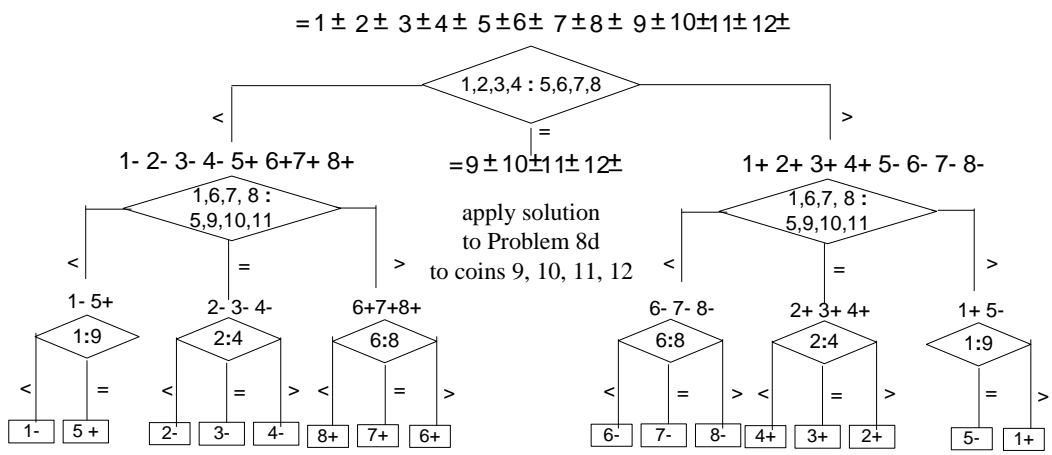

Here is a decision tree of an algorithm that solves the fake-coin puzzle for 12 coins in three weighings

Note: This problem is discussed on many puzzle-related sites on the Internet (see, e.g., http://www.cut-the-knot.com/blue/weight1.shtml). The attractiveness of the solution given above lies in its symmetry: the second weighings involve the same coins if the first one tips the scale either way, and the subsequent round of weighings involves the same pairs of coins. (In fact, the problem has a completely non-adaptive solution, i.e., a choice of what to put on the balance for the second weighing doesn't depend on the outcome of the first one, and a choice of what to weigh in the third round doesn't depend on what happened on either the first or second weighing.)

11. Any algorithm to assemble the puzzle can be represented by a binary tree whose leaves represents the single pieces and internal nodes represent connecting two sections (its children). Since each internal node in such a tree has two children, the leaves can be interpreted as extended nodes of a tree formed by its internal nodes. According to equality (4.5), the number of internal nodes (moves) is equal to $n - 1$, one less than the number of leaves (single pieces), for any such tree (assembling algorithm).

Note 1: Alternatively, one can reason that the task starts with n one-piece sections and ends with a single section. Since each move connects two sections and hence decreases the total number of sections by 1, the total

number of moves made by any algorithm that doesn't disconnect already connected pieces is equal to $n-1$.
Note 2: This puzzle was published in *Mathematics Magazine*, vol. 26, p. 169. See also Problem 11 in Exercises 5.3 for a better known version of this puzzle (chocolate bar puzzle).

Exercises 11.3

1. A game of chess can be posed as the following decision problem: given a legal positioning of chess pieces and information about which side is to move, determine whether that side can win. Is this decision problem decidable?

2. A certain problem can be solved by an algorithm whose running time is in $O(n^{\log_2 n})$. Which of the following assertions is true?

   a. The problem is tractable.

   b. The problem is intractable.

   c. Impossible to tell.

3. Give examples of the following graphs or explain why such examples cannot exist.

   a. graph with a Hamiltonian circuit but without an Eulerian circuit

   b. graph with an Eulerian circuit but without a Hamiltonian circuit

   c. graph with both a Hamiltonian circuit and an Eulerian circuit

   d. graph with a cycle that includes all the vertices but with neither a Hamiltonian circuit nor an Eulerian circuit

4.

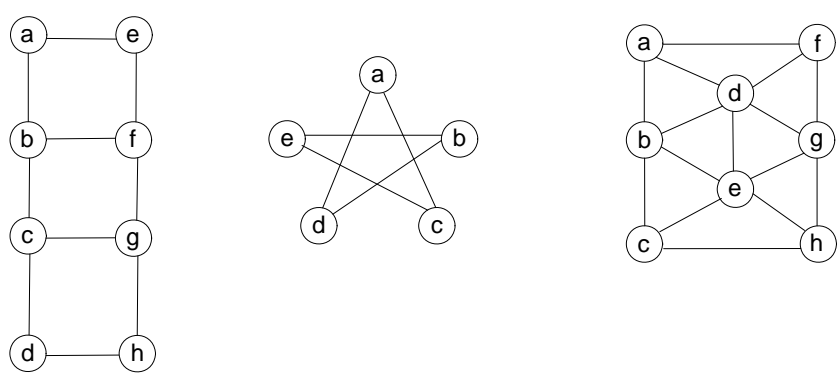

For each of the following graphs, find its chromatic number.

(a) (b) (c)

5. Design a polynomial-time algorithm for the graph 2-colorability problem: determine whether vertices of a given graph can be colored in two colors so that no two adjacent vertices are colored the same color.

6. Consider the following brute-force algorithm for solving the composite number problem: Check successive integers from 2 to $\lfloor n/2 \rfloor$ as possible divisors of n. If one of them divides n evenly, return yes (i.e., the number is composite), if none of them does, return no. Why does this algorithm not put the problem in class P?

7. State the decision version for each of the following problems and outline a polynomial-time algorithm that verifies whether or not a proposed solution solves the problem. (You may assume that a proposed solution represents a legitimate input to your verification algorithm.)

   a. knapsack problem

   b. bin packing problem

8. $\triangleright$ Show that the partition problem is polynomially reducible to the decision version of the knapsack problem.

9. $\triangleright$ Show that the following three problems are polynomially reducible to each other.

   (i) Determine, for a given graph $G = \langle V, E \rangle$ and a positive integer $m \leq |V|$, whether G contains a ***clique*** of size m or more. (A clique of size k in a graph is its complete subgraph of k vertices.)

   (ii) Determine, for a given graph $G = \langle V, E \rangle$ and a positive integer $m \leq |V|$, whether there is a ***vertex cover*** of size m or less for G. (A vertex cover of size k for a graph $G = \langle V, E \rangle$ is a subset $V' \subseteq V$ such that $|V'| = k$ and, for each edge $(u, v) \in E$, at least one of u and v belongs to V'.)

   (iii) Determine, for a given graph $G = \langle V, E \rangle$ and a positive integer $m \leq |V|$, whether G contains an ***independent set*** of size m or more. (An independent set of size k for a graph $G = \langle V, E \rangle$ is a subset $V' \subseteq V$ such that $|V'| = k$ and for all $u, v \in V'$, vertices u and v are *not* adjacent in G.)

10. Determine whether the following problem is *NP*-complete. Given several sequences of uppercase and lowercase letters, is it possible to select a letter from each sequence without selecting both the upper- and lowercase versions of any letter? For example, if the sequences are Abc, BC, aB, and ac, it is possible to choose A from the first sequence, B from the second and third, and c from the fourth. An example where there is no way to make the required selections is given by the four sequences AB, Ab, aB, and ab. [Kar86]

11.

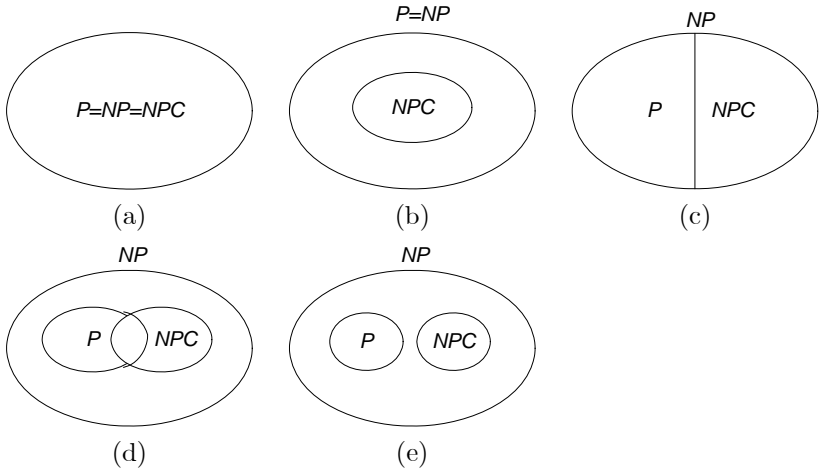

$\triangleright$ Which of the following diagrams do not contradict the current state of our knowledge about the complexity classes *P*, *NP*, and *NPC* (*NP*-

complete problems)?

12. King Arthur expects 150 knights for an annual dinner at Camelot. Unfortunately, some of the knights quarrel with each other, and Arthur knows who quarrels with whom. Arthur wants to seat his guests around a table so that no two quarreling knights sit next to each other.

    a. Which standard problem can be used to model King Arthur's task?

    b. As a research project, find a proof that Arthur's problem has a solution if each knight does not quarrel with at least 75 other knights.

Hints to Exercises 11.3

1. Check the definition of a decidable decision problem.

2. First, determine whether $n^{\log_2 n}$ is a polynomial function. Then, read carefully the definitions of tractable and intractable problems.

3. All four combinations are possible and none of the examples needs to be large.

4. Simply use the definition of the chromatic number. Solving Problem 5 first might be helpful but not necessary.

5. Use a depth-first search forest (or a breadth-first search forest) of a given graph.

6. What is a proper measure of an input's size for this problem?

7. See the formulation of the decision version of graph coloring and the verification algorithm for the Hamiltonian circuit problem given in the section.

8. You may start by expressing the partition problem as a linear equation with 0–1 variables x_i, $i = 1, ..., n$.

9. If you are not familiar with the notions of a clique, vertex cover, and independent set, it would be a good idea to start by finding a maximum-size clique, a minimum-size vertex cover, and a maximum-size independent set for a few simple graphs such as those in Problem 4. As far as Problem 9 is concerned, try to find a relationship between these three notions. You will find it useful to consider the *compliment* of your graph, which is the graph with the same vertices and the edges between vertices that are *not* adjacent in the graph itself.

10. The same problem in a different wording can be found in the section.

11. Just two of them do not contradict the current state of our knowledge about the complexity classes.

12. The problem you need is mentioned explicitly in the section.

Solutions to Exercises 11.3

1. Yes, it's decidable. Theoretically, we can simply generate all the games (i.e., all the sequences of all legal moves of both sides) from the position given and check whether one of them is a win for the side that moves next.

2. First, $n^{\log_2 n}$ grows to infinity faster than any polynomial function n^k. This follows immediately from the fact that while the exponent k of n^k is fixed, the exponent $\log_2 n$ of $n^{\log_2 n}$ grows to infinity. (More formally:

$$\lim_{n\to\infty} \frac{n^k}{n^{\log_2 n}} = \lim_{n\to\infty} n^{k-\log_2 n} = 0.)$$

We cannot say whether or not this algorithm solves the problem in polynomial time because the O-notation doesn't preclude the possibility that this algorithm is, in fact, polynomial-time. Even if this algorithm is not polynomial, there might be another which is. Hence, the correct answer is (c).

3.

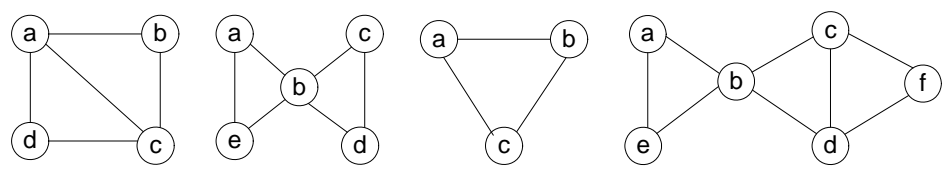

Here are examples of graphs required:

(a) (b) (c) (d)

a. Graph (a) has a Hamiltonian circuit ($a-b-c-d-a$) but no Eulerian circuit because it has vertices of odd degrees (a and c).

b. Graph (b) has an Eulerian circuit ($a-b-c-d-b-e-a$) but no Hamiltonian circuit. If a Hamiltonian circuit existed, we could consider a as its starting vertex without loss of generality. But then it would have to visit b at least twice: once to reach c and the other to return to a.

c. Graph (c) has both a Hamiltonian circuit and an Eulerian circuit ($a-b-c-a$).

d. Graph (d) has a cycle that includes all the vertices ($a-b-c-f-d-b-e-a$). It has neither a Hamiltonian circuit (by the same reason graph (b) doesn't) nor an Eulerian circuit (because vertices c and d have odd degrees).

4.

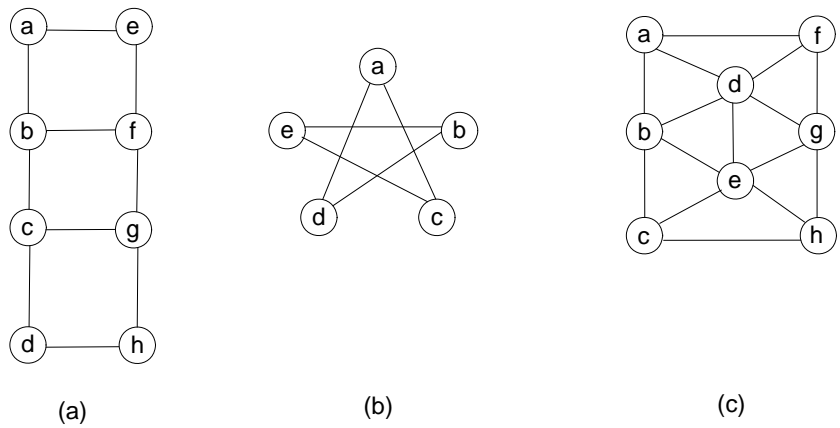

The chromatic numbers for the graphs below are 2, 3, and 4, respectively.

a. The chromatic number of graph (a) is 2 because we can assign color 1 to vertices a, f, c, and h and color 2 to vertices e, b, g, and d. (Note: This is an example of a bipartite graph. A *bipartite graph* is a graph whose vertices can be partitioned into two disjoint sets V_1 and V_2 so that every edge of the graph connects a vertex from V_1 and a vertex from V_2 . A graph is bipartite if and only if it doesn't have a cycle of an odd length.)

b. The chromatic number of graph (b) is 3. It needs at least 3 colors because it has an odd-length cycle: $a - c - e - b - d - a$ and 3 colors will suffice if we assign, for example, color 1 to vertices a and b, color 2 to vertices c and d, and color 3 to vertex e.

c. The chromatic number of graph (c) is 4. It needs at least 3 colors because it has cycles of length 3. But 3 colors will not suffice. If we try to use just 3 colors and assign, without loss of generality, colors 1, 2, and 3 to vertices a, f, and d, then we'll have to assign color 2 to vertex b and color 1 to vertex g. But then vertex e, being adjacent to b, d, and g, will require a different color, i.e., color 4. Coloring e with color 4 does yield a legitimate coloring with four colors, with c and h colored with, say, colors 1 and 3, respectively. Hence the chromatic number of this graph is equal to 4.

5. Consider a depth-first search forest obtained by a DFS traversal of a given graph. If the DFS forest has no back edges, the graph's vertices can be colored in two colors by alternating the colors on odd and even levels of the forest. (Hence, an acyclic graph is always 2-colorable.) If the DFS forest has back edges, it is clear that it is 2-colorable if and only if every back edge connects vertices on the levels of different parity: the one on an even level and the other on an odd level. This property can be checked

by a minor modification of depth-first search, which, of course, is a polynomial time algorithm.

Note: A breadth-first search forest can be used in the same manner. Namely, a graph is two colorable if and only if its BFS forest has no cross edges connecting vertices on the same level.

6. The brute-force algorithm is in $O(n)$. However, a proper measure of size for this problem is b, the number of bits in n's binary expansion. Since $b = \lfloor \log_2 n \rfloor + 1$, $O(n) = O(2^b)$.

7. a. Determine whether there is a subset of a given set of n items that fits into the knapsack and has a total value not less than a given positive integer m. To verify a proposed solution to this problem, sum up the weights and (separately) the values of the subset proposed: the weight sum should not exceed the knapsack's capacity, and the value sum should be not less than m. The time efficiency of this algorithm is obviously in $O(n)$.

   b. Determine whether one can place a given set of items into no more than m bins. A proposed solution can be verified by checking that the number of bins in this solution doesn't exceed m and that the sum of the sizes of the items assigned to the same bin doesn't exceed the bin capacity for each of the bins. The time efficiency of this algorithm is obviously in $O(n)$ where n is the number of items in the given instance.

8. The partition problem for n given integers s_i, $i = 1, ..., n$, can be expressed as a selection of 0–1 variables x_i, $i = 1, ..., n$ such that

$$\sum_{i=1}^{n} x_i s_i = \frac{1}{2} \sum_{i=1}^{n} s_i.$$

   This is equivalent to

$$2 \sum_{i=1}^{n} x_i s_i = \sum_{i=1}^{n} s_i \quad \text{or} \quad \sum_{i=1}^{n} x_i 2 s_i = \sum_{i=1}^{n} s_i.$$

   Denoting $w_i = 2s_i$, $W = \sum_{i=1}^{n} s_i$, and selecting $m = W$ as the value's lower bound in the decision knapsack problem, we obtain the following (equivalent) instance of the latter:

$$\sum_{i=1}^{n} x_i w_i \geq m \ (m = W)$$
$$\sum_{i=1}^{n} x_i w_i \leq W$$
$$x_i \in \{0, 1\} \text{ for } i = 1, ..., n.$$

9. The reductions follow from the following result (see, e.g., [Gar79]), which immediately follows from the definitions of the clique, independent set, vertex cover, and that of the complement graph: For any graph $G = \langle V, E \rangle$ and subset $V' \subseteq V$, the following statements are equivalent:

   i. V' is a vertex cover for G.
   ii. $V - V'$ is an independent set for G.
   iii. $V - V'$ is a clique in the complement of G.

10. Since the problem is a different wording of the CNF-satisfiability problem, it is NP-complete.

11.

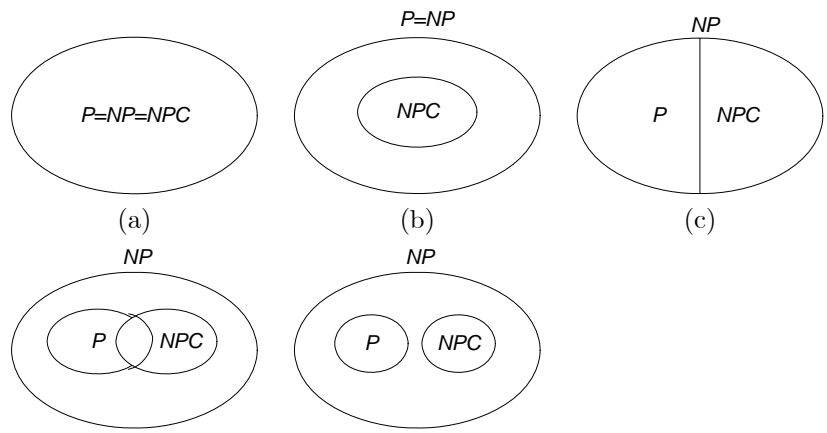

The given diagrams are:

(a) (b) (c) (d) (e)

   (a) is impossible because the trivial decision problem whose solution is "yes" for all inputs is clearly not NP-complete.

   (b) is possible (depicts the case of $P = NP$)

   (c) is impossible because, as mentioned in Section 11.3, there must exist problems in NP that are neither in P nor NP-complete, provided $P \neq NP$.

   (d) is impossible because it implies the existence of an NP-complete problem that is in P, which requires $P = NP$.

   (e) is possible (depicts the case of $P \neq NP$).

12. a. Create a graph in which vertices represent the knights and an edge connects two vertices if and only if the knights represented by the vertices can sit next to each other. Then a solution to King Arthur's problem exits if and only if the graph has a Hamiltonian circuit.

b. According to Dirac's theorem, a graph with $n \geq 3$ vertices has a Hamiltonian circuit if the degree of each of its vertices is greater than or equal to $n/2$. A more general sufficient condition—the sum of degrees for each pair of nonadjacent vertices is greater than or equal to n—is due to Ore (see, e.g., *Graph Theory and Its Applications* by J. Gross and J. Yellen, CRC Press, 1999).

Exercises 11.4

1. Some textbooks define the number of significant digits in the approximation of number α^* by number α as the largest nonnegative integer k for which
$$\frac{|\alpha - \alpha^*|}{|\alpha^*|} < 5 \cdot 10^{-k}.$$
According to this definition, how many significant digits are there in the approximation of π by
a. 3.1415? b. 3.1417?

2. If $\alpha = 1.5$ is known to approximate some number α^* with the absolute error not exceeding 10^{-2}, find

   a. the range of possible values of α^*.

   b. the range of the relative errors of these approximations.

3. Find the approximate value of $\sqrt{e} = 1.648721...$ obtained by the fifth-degree Taylor's polynomial about 0 and compute the truncation error of this approximation. Does the result agree with the theoretical prediction made in the section?

4. Derive formula (11.7) of the composite trapezoidal rule.

5. Use the composite trapezoidal rule with $n = 4$ to approximate the following definite integrals. Find the truncation error of each approximation and compare it with the one given by formula (11.9).

   a. $\int_0^1 x^2 dx$ b. $\int_1^3 \frac{1}{x} dx$

6. ▷ If $\int_0^1 e^{\sin x} dx$ is to be computed by the composite trapezoidal rule, how large should the number of subintervals be to guarantee a truncation error smaller than 10^{-4}? What about 10^{-6}?

7. Solve the two systems of linear equations and indicate whether they are ill-conditioned.
a.
$$\begin{aligned} 2x + 5y &= 7 \\ 2x + 5.000001y &= 7.000001 \end{aligned}$$
b.
$$\begin{aligned} 2x + 5y &= 7 \\ 2x + 4.999999y &= 7.000002 \end{aligned}$$

8. Write a computer program for solving equation $ax^2 + bx + c = 0$.

9. a.▶ Prove that for any nonnegative number D, the sequence of Newton's method for computing $\sqrt{D}$ is strictly decreasing and converges to $\sqrt{D}$ for any value of the initial approximation $x_0 > \sqrt{D}$.

b.▶ Prove that if $0.25 \leq D < 1$ and $x_0 = (1 + D)/2$, no more than four iterations of Newton's method are needed to guarantee that

$$|x_n - \sqrt{D}| < 4 \cdot 10^{-15}.$$

10. Apply four iterations of Newton's method to compute $\sqrt{3}$ and estimate the absolute and relative errors of this approximation.

Hints to Exercises 11.4

1. As the given definition of the number of significant digits requires, compute the relative errors of the approximations. One of the answers does not agree with our intuitive idea of this notion.

2. Use the definitions of the absolute and relative errors and properties of the absolute value.

3. Compute the value of $\sum_{i=0}^{5} \frac{0.5^i}{i!}$ and the magnitude of the difference between it and $\sqrt{e} = 1.648721....$

4. Apply the formula for the area of a trapezoid to each of the n approximating trapezoid strips and sum them up.

5. Apply formulas (11.7) and (11.9).

6. Find an upper bound for the second derivative of $e^{\sin x}$ and use formula (11.9) to find a value of n guaranteeing the truncation error smaller than a given error limit ε.

7. A similar problem is discussed in the section.

8. At the very least, your program should implement all the improvements mentioned in the section. Also, your program should handle correctly the case of $a = 0$.

9. a. Prove that every element x_n of the sequence is (i) positive, (ii) greater than $\sqrt{D}$ (by computing $x_{n+1} - \sqrt{D}$), and (iii) decreasing (by computing $x_{n+1} - x_n$). Then take the limit of both sides of equality (11.15) as n goes to infinity.

   b. Use the equality

$$x_{n+1} - \sqrt{D} = \frac{(x_n - \sqrt{D})^2}{2x_n}.$$

10. It is done for $\sqrt{2}$ in the section.

Solutions to Exercises 11.4

1. a. For $\alpha = 3.1415$, the relative error of the approximation is

$$\frac{|\alpha - \alpha^*|}{|\alpha^*|} = \frac{|3.1415 - \pi|}{\pi} \approx 2.9 \cdot 10^{-5}.$$

Since $2.9 \cdot 10^{-5} < 5 \cdot 10^{-5}$ but $2.9 \cdot 10^{-5} > 5 \cdot 10^{-6}$, the number of significant digits is 5.

b. For $\alpha = 3.1417$, the relative error of the approximation is

$$\frac{|\alpha - \alpha^*|}{|\alpha^*|} = \frac{|3.1417 - \pi|}{\pi} \approx 3.4 \cdot 10^{-5}.$$

Since $3.4 \cdot 10^{-5} < 5 \cdot 10^{-5}$ but $3.4 \cdot 10^{-5} > 5 \cdot 10^{-6}$, the number of significant digits is also 5. (Note that the correct value of π is 3.14159265....)

2. Since $|\alpha - \alpha^*| \leq 10^{-2}$ is equivalent to $\alpha - 10^{-2} \leq \alpha^* \leq \alpha + 10^{-2}$,

$$1.49 \leq \alpha^* \leq 1.51.$$

These bounds imply the following for the possible values of the relative error

$$0 \leq \frac{|\alpha - \alpha^*|}{|\alpha^*|} \leq \frac{10^{-2}}{1.49}.$$

3. $\sum_{i=0}^{5} \frac{0.5^i}{i!} = 1.648697916 \approx 1.6487$. The absolute error of approximating $\sqrt{e} = 1.648721....$ by this sum is 0.00002..., which is smaller than the required 10^{-4} (see the text immediately following formula (11.8)).

4.

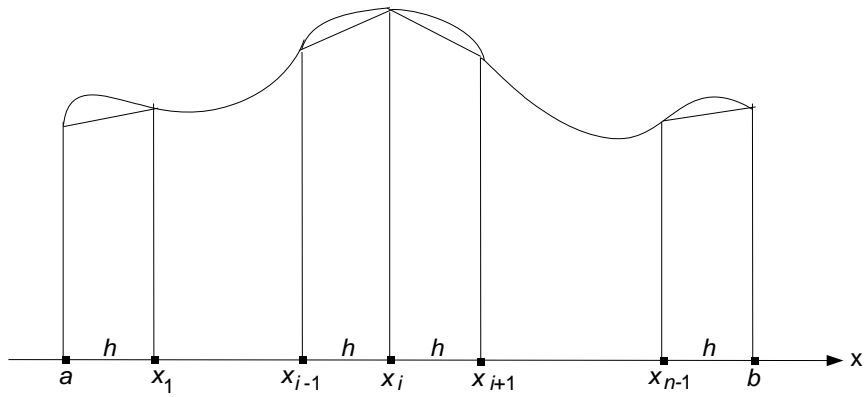

The composite trapezoidal rule is based on dividing the interval $a \leq x \leq b$ into n equal subintervals of length $h = (b-a)/n$ by the points $x_i = a + ih$ for $i = 0, 1, ..., n$ and approximating the area between the graph of $f(x)$ and the x axis (equal to $\int_a^b f(x)dx$) by the sum of the areas of the trapezoid

strips:

The area of the ith such trapezoid (with the lengths of two parallel sides $f(x_i)$ and $f(x_{i+1})$ and height h) is obtained by the standard formula

$$A_i = \frac{h}{2}[f(x_i) + f(x_{i+1})].$$

The entire area A is approximated by the sum of these areas:

$$\begin{aligned}
\int_a^b f(x)dx &= \sum_{i=0}^{n-1} A_i \approx \sum_{i=0}^{n-1} \frac{h}{2}[f(x_i) + f(x_{i+1})] \\
&= \frac{h}{2}[f(x_0) + f(x_1) + f(x_1) + f(x_2) + ... + f(x_{n-1}) + f(x_n)] \\
&= \frac{h}{2}[f(a) + 2\sum_{i=1}^{n-1} f(x_i) + f(b)].
\end{aligned}$$

5. a. Applying formula (11.7) to function $f(x) = x^2$ on the interval $0 \le x \le 1$ divided into four equal subintervals of length $h = (1-0)/4 = 0.25$ yields

$$\int_0^1 x^2 dx \approx \frac{0.25}{2}[0^2 + 2(0.25^2 + 0.5^2 + 0.75^2) + 1^2] = 0.34375.$$

The exact value is

$$\int_0^1 x^2 dx = \frac{1}{3} = 0.\bar{3}.$$

Hence, the (magnitude of) truncation error of this approximation is $0.34375 - 0.\bar{3} = 0.01041\bar{6}$.
Formula (11.9) yields the following upper bound for the magnitude of the truncation error:

$$\frac{(b-a)h^2}{12} M_2 = \frac{(1-0)0.25^2}{12} 2 = 0.01041\bar{6},$$

which is exactly equal to the actual magnitude of the truncation error.

b. Applying formula (11.7) to function $f(x) = 1/x$ on the interval $1 \leq x \leq 3$ divided into four equal subintervals of length $h = (3-1)/4 = 0.5$ yields

$$\int_1^3 \frac{1}{x}dx \approx \frac{0.5}{2}[\frac{1}{1} + 2(\frac{1}{1.5} + \frac{1}{2} + \frac{1}{2.5}) + \frac{1}{3}] = 1.11\bar{6}.$$

The exact value is

$$\int_1^3 \frac{1}{x}dx = \ln 3 - \ln 1 = 1.09861....$$

Hence, the (magnitude of) truncation error of this approximation is $1.11\bar{6} - 1.09861... = 0.01805...$
Before we use formula (11.9), let us find

$$M_2 = \max_{1 \leq x \leq 3} |f''(x)| \text{ where } f(x) = \frac{1}{x}.$$

Since $f(x) = 1/x$, $f'(x) = -1/x^2$ and $f''(x) = 2/x^3$, $M_2 = 2$. Formula (11.9) yields the following upper bound for the magnitude of the truncation error:

$$\frac{(b-a)h^2}{12}M_2 = \frac{(3-1)0.5^2}{12}2 = \frac{1}{12} = 0.08\bar{3},$$

which is (appropriately) larger than the actual truncation error of 0.01805....

6. Since $f(x) = e^{\sin x}$, $f'(x) = e^{\sin x}\cos x$ and

$$\begin{aligned} f''(x) &= [e^{\sin x}\cos x]' = [e^{\sin x}]'\cos x + e^{\sin x}[\cos x]' = e^{\sin x}\cos^2 x - e^{\sin x}\sin x \\ &= e^{\sin x}(\cos^2 x - \sin x) = e^{\sin x}(1 - \sin^2 x - \sin x). \end{aligned}$$

Since $\sin x$ is increasing from 0 to $\sin 1$ and $1 - \sin^2 x - \sin x$ is decreasing from 1 to $1 - \sin^2 1 - \sin 1 \approx -0.55$ on the interval $0 \leq x \leq 1$,

$$|f''(x)| = |e^{\sin x}(1 - \sin^2 x - \sin x)| = e^{\sin x}|1 - \sin^2 x - \sin x| < e^{\sin 1} < e^1 < 3.$$

Using formula (11.9), we get

$$\frac{b-a}{12}\left(\frac{b-a}{n}\right)^2 M_2 < \frac{1}{12}\frac{1}{n^2}3 < \varepsilon,$$

where ε is a given upper error limit. Solving the last inequality for n yields

$$n^2 > \frac{1}{4\varepsilon} \quad \text{or} \quad n > \frac{1}{2\sqrt{\varepsilon}}.$$

Hence, the answers for $\varepsilon = 10^{-4}$ and $\varepsilon = 10^{-6}$ are $n > 50$ and $n > 500$, respectively.

7. The solution to the first system is $x = 1$, $y = 1$; the solution to the second one is $x = 8.5$, $y = -2$. Both systems are ill-conditioned.

8. In addition to the points made in Section 11.4 about solving quadratic equations, the program should handle correctly the case of $a = 0$ as well: If $b \neq 0$, the equation $bx = c$ has a single root $x = -b/c$. If $b = 0$ and $c \neq 0$, the equation $0x = c$ has no roots. If $b = 0$ and $c = 0$, any number is a root of $0x = 0$.

9. a. Let us prove by induction that $x_n > \sqrt{D}$ for $n = 0, 1, ...,$ if $x_0 > \sqrt{D}$. Indeed, $x_0 > \sqrt{D}$ by assumption. Further, assuming that $x_n > \sqrt{D}$, we can prove that this implies that $x_{n+1} > \sqrt{D}$ as follows:

$$x_{n+1} - \sqrt{D} = \frac{1}{2}(x_n + \frac{D}{x_n}) - \sqrt{D} = \frac{x_n^2 - 2x_n\sqrt{D} + D}{2x_n} = \frac{(x_n - \sqrt{D})^2}{2x_n} > 0.$$

Now, consider

$$x_{n+1} - x_n = \frac{1}{2}(x_n + \frac{D}{x_n}) - x_n = \frac{1}{2}(\frac{D}{x_n} - x_n) = \frac{D - x_n^2}{2x_n} < 0,$$

i.e., the sequence $\{x_n\}$ is strictly decreasing. Since it is also bound below (e.g., by $\sqrt{D}$), it must have a limit (to be denoted by l) according to a well-known theorem of calculus. Taking the limit of both sides of

$$x_{n+1} = \frac{1}{2}(x_n + \frac{D}{x_n})$$

as n goes to infinity yields

$$l = \frac{1}{2}(l + \frac{D}{l}),$$

whose nonnegative solution is $l = \sqrt{D}$.

(Note that $x_0 = (1+D)/2 > \sqrt{D}$ for any $D \neq 1$ because $(1+D)/2 - \sqrt{D} = (1-\sqrt{D})^2/2 > 0$. If $D = 1$, $x_0 = (1+D)/2 = 1$ and all the other elements of the approximation sequence are also equal to 1.)

b. We will take advantage of the equality

$$x_{n+1} - \sqrt{D} = \frac{(x_n - \sqrt{D})^2}{2x_n},$$

which was derived in the solution to part (a) above. Since $x_0 = (1 + D)/2 > \sqrt{D}$ for any $D \neq 1$, according to the fact proved by induction in part (a) $x_n > \sqrt{D} \geq 0.5$. Therefore,

$$x_{n+1} - \sqrt{D} = \frac{(x_n - \sqrt{D})^2}{2x_n} \leq (x_n - \sqrt{D})^2.$$

Applying the last inequality n times yields

$$|x_n - \sqrt{D}| \leq (x_{n-1} - \sqrt{D})^2 \leq (x_{n-2} - \sqrt{D})^4 \leq .. \leq (x_0 - \sqrt{D})^{2^n}.$$

For $0.25 \leq D < 1$, $0.5 \leq \sqrt{D} < 1$, and hence

$$x_0 - \sqrt{D} = \frac{1+D}{2} - \sqrt{D} = \frac{(1 - 2\sqrt{D} + D)}{2} = \frac{(1-\sqrt{D})^2}{2} \leq 2^{-3}.$$

By combining the last two inequalities, we obtain

$$|x_n - \sqrt{D}| \leq (x_0 - \sqrt{D})^{2^n} \leq 2^{-3 \cdot 2^n}.$$

In particular, for $n = 4$,

$$|x_4 - \sqrt{D}| \leq 2^{-48} < 4 \cdot 10^{-15}.$$

10. We will roundoff the numbers to 6 decimal places.

$$\begin{aligned}
x_0 &= \frac{1}{2}(1+3) = 2.000000 \\
x_1 &= \frac{1}{2}(x_0 + \frac{3}{x_0}) = 1.750000 \\
x_2 &= \frac{1}{2}(x_1 + \frac{3}{x_1}) \doteq 1.732143 \\
x_3 &= \frac{1}{2}(x_2 + \frac{3}{x_2}) \doteq 1.732051 \\
x_4 &= \frac{1}{2}(x_3 + \frac{3}{x_3}) \doteq 1.732051
\end{aligned}$$

Thus, $x_4 \doteq 1.732051$ and, had we continued, all other approximations would've been the same. The exact value of $\sqrt{3}$ is 1.73205080.... Hence, we can bound the absolute error by

$$1.732051 - 1.73205080... < 2 \cdot 10^{-7}$$

and the relative error by

$$\frac{1.732051 - 1.73205080...}{1.73205080...} < \frac{2 \cdot 10^{-7}}{1.73205080} < 1.2 \cdot 10^{-7}.$$

This file contains the exercises, hints, and solutions for Chapter 12 of the book "Introduction to the Design and Analysis of Algorithms," 3rd edition, by A. Levitin. The problems that might be challenging for at least some students are marked by ▷; those that might be difficult for a majority of students are marked by ▶ .

Exercises 12.1

1. a. Continue the backtracking search for a solution to the four-queens problem, which was started in this section, to find the second solution to the problem.

   b. Explain how the board's symmetry can be used to find the second solution to the four-queens problem.

2. a. Which is the *last* solution to the five-queens problem found by the backtracking algorithm?

   b. Use the board's symmetry to find at least four other solutions to the problem.

3. a. Implement the backtracking algorithm for the n-queens problem in the language of your choice. Run your program for a sample of n values to get the numbers of nodes in the algorithm's state-space trees. Compare these numbers with the numbers of candidate solutions generated by the exhaustive-search algorithm for this problem.

   b. For each value of n for which you run your program in part a, estimate the size of the state-space tree by the method described in Section 12.1 and compare the estimate with the actual number of nodes you obtained.

4. ▶ Design a linear-time algorithm that finds a solution to the n-queens problem for any $n \geq 4$.

5.

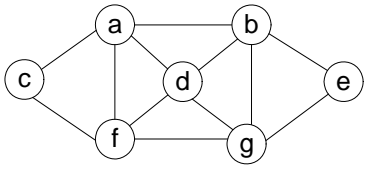

Apply backtracking to the problem of finding a Hamiltonian circuit in the following graph.

6. Apply backtracking to solve the 3-coloring problem for the graph in Figure 12.3a.

7. Generate all permutations of {1, 2, 3, 4} by backtracking.

8. a. Apply backtracking to solve the following instance of the subset-sum problem: $A = \{1, 3, 4, 5\}$ and $d = 11$.

   b. Will the backtracking algorithm work correctly if we use just one of the two inequalities to terminate a node as nonpromising?

9. The general template for backtracking algorithms, which was given in Section 12.1, works correctly only if no solution is a prefix to another solution to the problem. Change the pseudocode to work correctly for such problems as well.

10. Write a program implementing a backtracking algorithm for

    a. the Hamiltonian circuit problem.

    b. the m-coloring problem.

11.

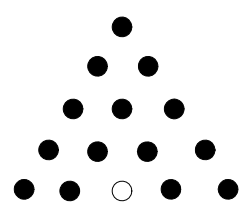

Puzzle pegs This puzzle-like game is played on a board with 15 small holes arranged in an equilateral triangle. In an initial position, all but one of the holes are occupied by pegs, as in the example shown below. A legal move is a jump of a peg over its immediate neighbor into an empty square opposite; the jump removes the jumped-over neighbor from the board.

    Design and implement a backtracking algorithm for solving the following versions of this puzzle.

    a. Starting with a given location of the empty hole, find a shortest sequence of moves that eliminates 14 pegs with no limitations on the final position of the remaining peg.

    b. Starting with a given location of the empty hole, find a shortest sequence of moves that eliminates 14 pegs with the remaining peg at the empty hole of the initial board.

Hints to Exercises 12.1

1. a. Resume the algorithm by backtracking from the first solution's leaf.

   b. How can you get the second solution from the first one by exploiting a symmetry of the board?

2. Think backtracking applied backward.

3. a. Take advantage of the general template for backtracking algorithms. You will have to figure out how to check whether no two queens attack each other in a given placement of the queens.

   To make your comparison with an exhaustive-search algorithm easier, you may consider the version that finds all the solutions to the problem without taking advantage of the symmetries of the board. Also note that an exhaustive-search algorithm can try either all placements of n queens on n distinct squares of the $n \times n$ board, or only placements of the queens in different rows, or only placements in different rows and different columns.

   b. Although it is interesting to see how accurate such an estimate is for a single random path, you would want to compute the average of several of them to get a reasonably accurate estimate of the tree size.

4. Consider separately six cases of different remainders of the division of n by 6. The cases of $n \bmod 6 = 2$ and $n \bmod 6 = 3$ are harder than the others and require an adjustment of a greedy placement of the queens.

5. Another instance of this problem is solved in the section.

6. Note that without loss of generality, you can assume that vertex a is colored with color 1 and hence associate this information with the root of the state-space tree.

7. This application of backtracking is quite straightforward.

8. a. Another instance of this problem is solved in the section.

   b. Some of the nodes will be deemed promising when, in fact, they are not.

9. A minor change in the template given does the job.

10. n/a

11. Make sure that your program does not duplicates tree nodes for the same board position. And, of course, if a given instance of the puzzle does not have a solution, your program should issue a message to that effect.

Solutions to Exercises 12.1

1. a. The second solution reached by the backtracking algorithm is

	1	2	3	4
1			Q	
2	Q			
3				Q
4		Q		

b. The second solution can be found by reflection of the first solution with respect to the vertical line through the middle of the board:

	1	2	3	4
1		Q		
2				Q
3	Q			
4			Q	

$\Longrightarrow$

	1	2	3	4
1			Q	
2	Q			
3				Q
4		Q		

2. a. The last solution to the 5-queens puzzle found by backtracking last is

	1	2	3	4	5
1					Q
2			Q		
3	Q				
4				Q	
5		Q			

It is obtained by placing each queen in the last possible column of the queen's row, staring with the first queen and ending with the fifth one. (Any placement with the first queen in column $j < 5$ is found by the backtracking algorithm before a placement with the first queen in column 5, and so on.)

b. The solution obtained using the board's symmetry with respect to its middle row is

	1	2	3	4	5
1					Q
2			Q		
3	Q				
4				Q	
5		Q			

$\Longrightarrow$

	1	2	3	4	5
1		Q			
2				Q	
3	Q				
4			Q		
5					Q

The solution obtained using the board's symmetry with respect to its middle column is

	1	2	3	4	5
1					Q
2			Q		
3	Q				
4				Q	
5		Q			

$\Longrightarrow$

	1	2	3	4	5
1	Q				
2			Q		
3					Q
4		Q			
5				Q	

The solution obtained using the board's symmetry with respect to its main north-west–south-east diagonal is

	1	2	3	4	5
1					Q
2			Q		
3	Q				
4				Q	
5		Q			

$\Longrightarrow$

	1	2	3	4	5
1			Q		
2					Q
3		Q			
4				Q	
5	Q				

The solution obtained using the board's symmetry with respect to its main south-west–north-east diagonal is

	1	2	3	4	5
1					Q
2			Q		
3	Q				
4				Q	
5		Q			

$\Longrightarrow$

	1	2	3	4	5
1					Q
2		Q			
3				Q	
4	Q				
5			Q		

3. For a discussion of efficient implementations of the backtracking algorithm for the n-queens problem, see Timothy Rolfe, "Optimal Queens," *Dr. Dobb's Journal,* May 2005, pp. 32–37.

4.

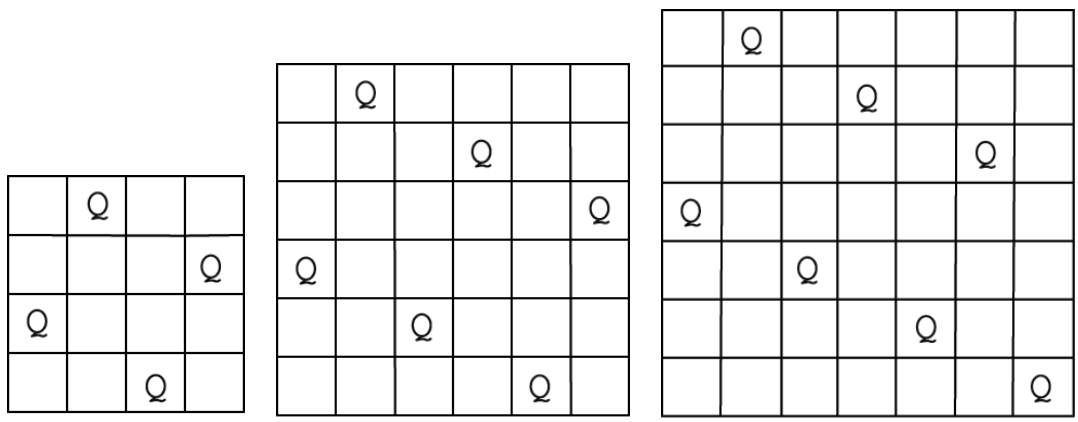

The solution for $n = 4$ obtained by backtracking in the text (see Figure 12.2) suggests the following structure of solutions for other even n's. For the first $n/2$ rows, place the queens in columns 2, 4, ..., $n/2$; for the last $n/2$ rows, place the queens in columns 1, 3, ..., $n - 1$. Indeed, this works not only for any $n = 4+6k$, but also for any $n = 6k$. Moreover, since none of these solutions places a queen on the main diagonal, the solution can be extended to yield a solution for the next value of n by just adding a queen in the last column of the last row (see the figures below for examples).

(a) (b) (c)

Solutions to the n-queens problems for (a) $n = 4$; (b) $n = 6$; (c) $n = 7$

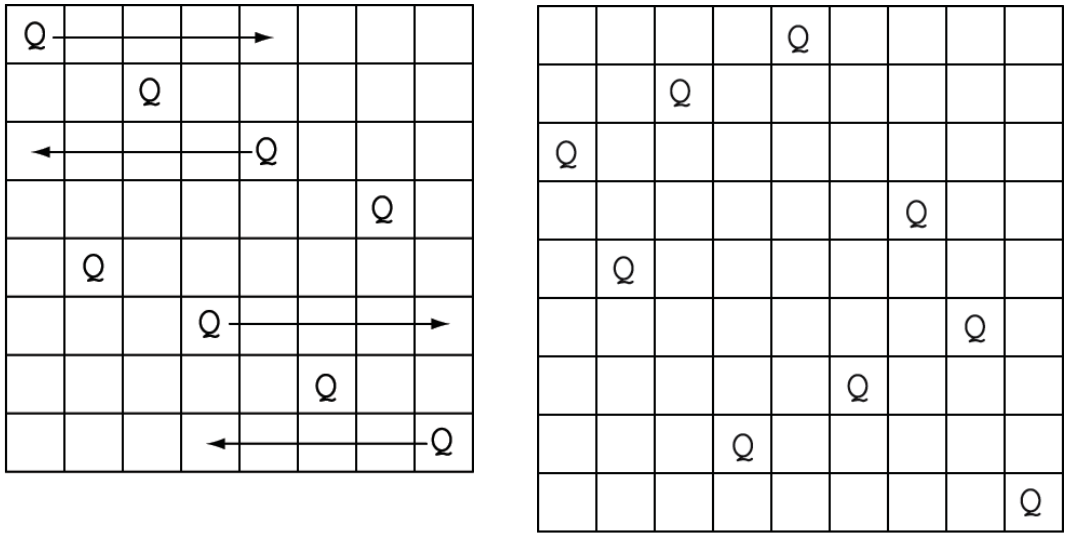

Unfortunately, this does not work for $n = 8 + 6k$. Although it is possible to place queens on such boards as it was done above and then rearrange them, it is easier to start with queens in odd-numbered columns of the first $n/2$ rows followed by queens in even-number columns. Then we can get a nonattacking position by exchanging the columns of the queens in rows 1 and $n/2 - 1$ and the columns of the queens in rows $n/2 + 2$ and n (see the case of $n = 8$ below). Since the solution obtained in this way has no queen on the main diagonal, it can be expanded to a solution for $n = 9 + 6k$ by placing the extra queen at the

last column of the last row of the larger board.

(d) (e)

Solutions to the n-queens problems for (d) $n = 8$ and (e) $n = 9$

Thus we have the following algorithm that generates column numbers for placing $n > 3$ queens in consecutive rows of an $n \times n$ board.

Compute the remainder r of division n by 6.

Case 1 (r is neither 2 nor 3): Write a list of the consecutive even numbers from 2 to n inclusive and append to it the consecutive odd numbers from 1 to n inclusive.

Case 2 (r is 2): Write a list of the consecutive odd numbers from 1 to n inclusive and then swap the first and penultimate numbers. Append to the list the consecutive even numbers from 2 to n inclusive and then swap number 4 and the last number in the expanded list.

Case 3 (r is 3) Apply the directives of Case 2 to $n - 1$ instead of n and append n to the created list.

Note: The n-queens problem is one of the most well-known problems in recreational mathematics, which has attracted the attention of mathematicians since the middle of the 19th century. The search for efficient algorithms for solving it started much later, of course. Among a variety of approaches, solving the problem by backtracking—as it's done in the text—has become a standard way to introduce this general technique in algorithm textbooks. In addition to the educational merits, backtracking has the advantage of finding, at least in principle, all the solutions to the problem. If just one solution is the goal, much simpler methods can be employed. The survey paper by J. Bell and B. Stevens [Bel09] contains more than half a dozen sets of formulas for direct computation of queens' positions, including the earliest one by E. Pauls published in 1874.

Surprisingly, this alternative has been all but ignored by computer scientists until B. Bernhardsson alerted the community of its existence in "Explicit solutions to the n-queens problem for all n," *SIGART Bulletin*, vol. 2, issue 2, (April 1991), p. 7.

The above algorithm follows an outline by D. Ginat in his Colorful Challenges column.(*SIGCSE Bulletin*, vol. 38, no. 2, June 2006, 21–22). It is rather straightforward in that it places queens in the first available square of each row of the board. The nontrivial part is that for some n's we have to start with the second square in the first row, and for some n's we have to swap two pairs of queens to satisfy the nonattacking requirement. It is also worth noting that the solutions for $n \times n$ boards where n is odd are obtained, in fact, as extensions of the solutions for $(n\text{-}1)\times(n\text{-}1)$ boards.

5.

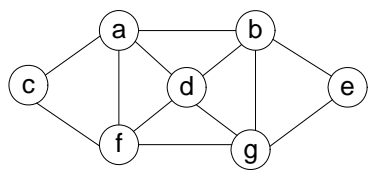

Finding a Hamiltonian circuit in the graph

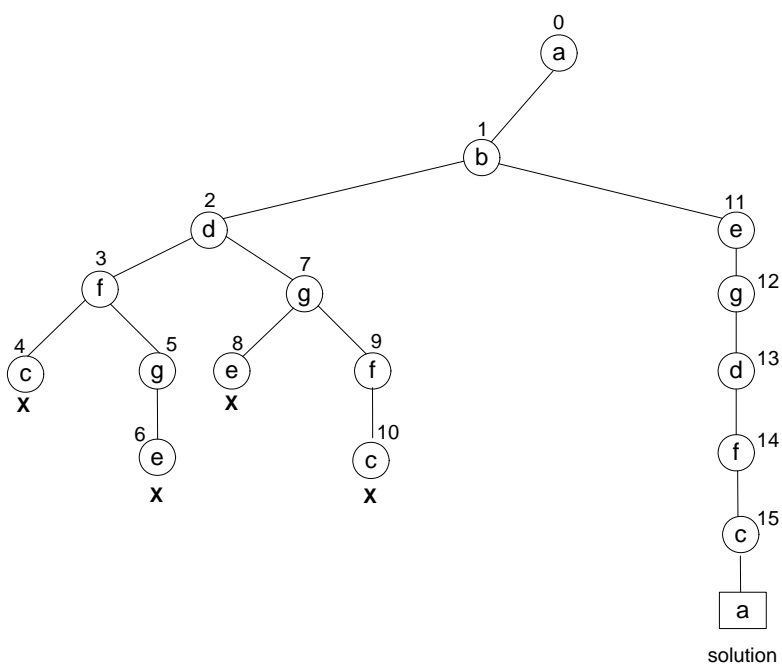

by backtracking yields the following state-space tree:

6.

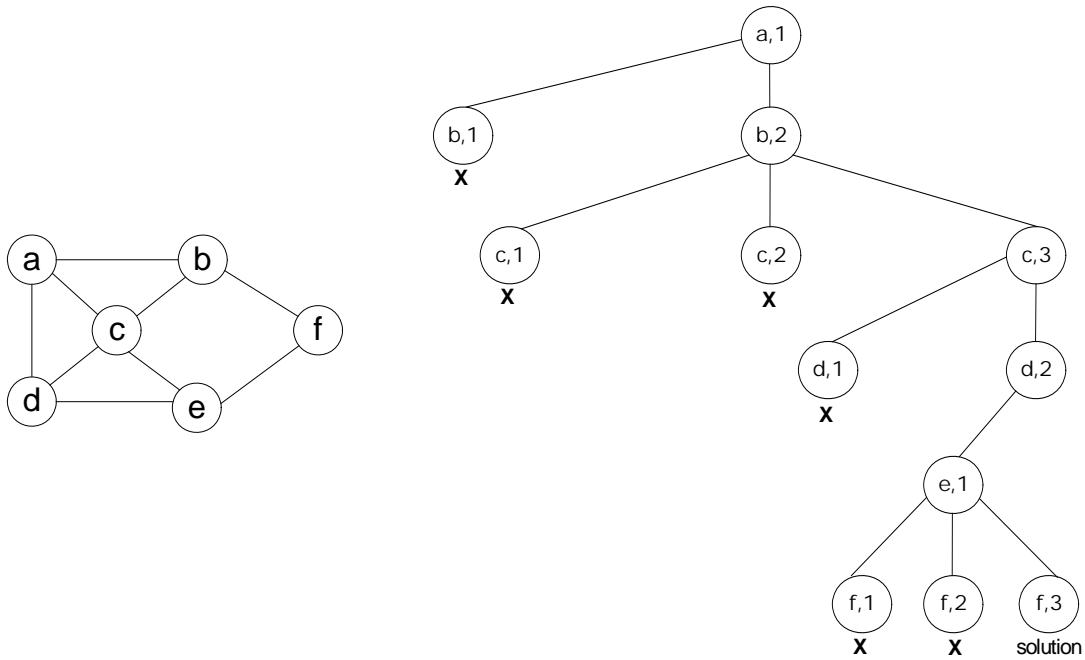

Here are the graph and a state-space tree for solving the 3-coloring problem

for it using backtracking

7.

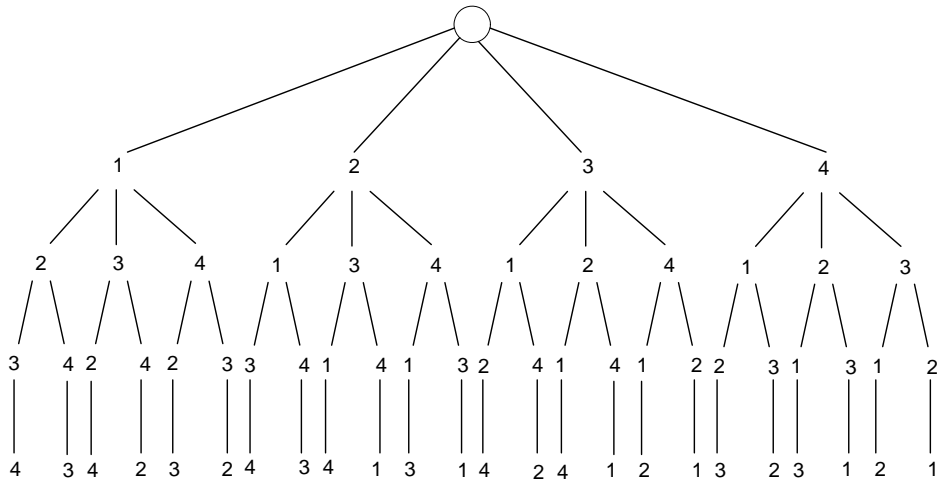

Here is a state-space tree for generating all permutations of {1, 2, 3, 4} by backtracking:

8. a.

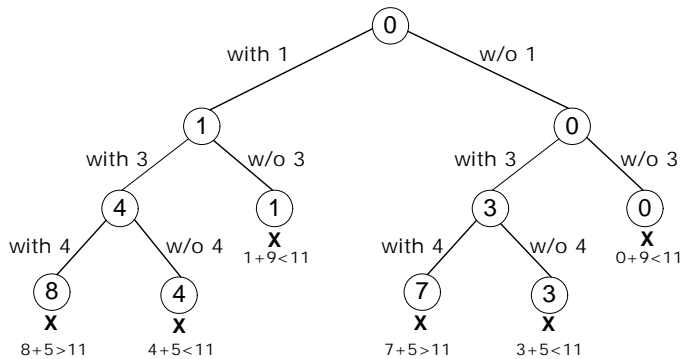

Here is a state-space tree for the given instance of the subset-sum problem: $A = \{1, 3, 4, 5\}$ and $d = 11$:

There is no solution to this instance of the problem.

b. The algorithm will still work correctly but the state-space tree will contain more nodes than necessary.

9. Eliminate **else** from the template's pseudocode.

10. n/a

11. n/a

Exercises 12.2

1. What data structure would you use to keep track of live nodes in a best-first branch-and-bound algorithm?

2. Solve the same instance of the assignment problem as the one solved in the section by the best-first branch-and-bound algorithm with the bounding function based on matrix columns rather than rows.

3. a. Give an example of the best-case input for the branch-and-bound algorithm for the assignment problem.

   b. In the best case, how many nodes will be in the state-space tree of the branch-and-bound algorithm for the assignment problem?

4. Write a program for solving the assignment problem by the branch-and-bound algorithm. Experiment with your program to determine the average size of the cost matrices for which the problem is solved in a given amount of time, say, 1 minute on your computer.

5. Solve the following instance of the knapsack problem by the branch-and-bound algorithm:

item	weight	value
1	10	\$100
2	7	\$63
3	8	\$56
4	4	\$12

$W = 16$

6. a. Suggest a more sophisticated bounding function for solving the knapsack problem than the one used in the section.

   b. Use your bounding function in the branch-and-bound algorithm applied to the instance of Problem 5.

7. Write a program to solve the knapsack problem with the branch-and-bound algorithm.

8. a. Prove the validity of the lower bound given by formula (12.2) for instances of the traveling salesman problem with integer symmetric matrices of intercity distances.

   b. How would you modify lower bound (12.2) for nonsymmetric distance matrices?

9.

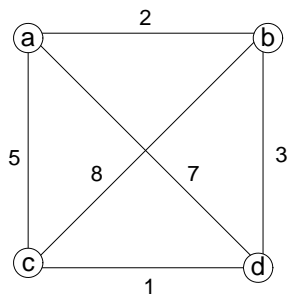

Apply the branch-and-bound algorithm to solve the traveling salesman

problem for the following graph:

(We solved this problem by exhaustive search in Section 3.4.)

10. As a research project, write a report on how state-space trees are used for programming such games as chess, checkers, and tic-tac-toe. The two principal algorithms you should read about are the minimax algorithm and alpha-beta pruning.

Hints to Exercises 12.2

1. What operations does a best-first branch-and-bound algorithm perform on the live nodes of its state-space tree?

2. Use the smallest numbers selected from the columns of the cost matrix to compute the lower bounds. With this bounding function, it's more logical to consider four ways to assign job 1 for the nodes on the first level of the tree.

3. a. Your answer should be an $n \times n$ matrix with a simple structure making the algorithm work the fastest.

   b. Sketch the structure of the state-space tree for your answer to part (a).

4. n/a

5. A similar problem is solved in the section.

6. Take into account more than a single item from those not included in the subset under consideration.

7. n/a

8. A Hamiltonian circuit must have exactly two edges incident with each vertex of the graph.

9. A similar problem is solved in the section.

10. n/a

Solutions to Exercises 12.2

1. The heap and min-heap for maximization and minimization problems, respectively.

2. The instance discussed in the section is specified by the matrix

$$C = \begin{array}{cccc} \text{job 1} & \text{job 2} & \text{job 3} & \text{job 4} & \\ 9 & 2 & 7 & 8 & \text{person } a \\ 6 & 4 & 3 & 7 & \text{person } b \\ 5 & 8 & 1 & 8 & \text{person } c \\ 7 & 6 & 9 & 4 & \text{person } d \end{array}$$

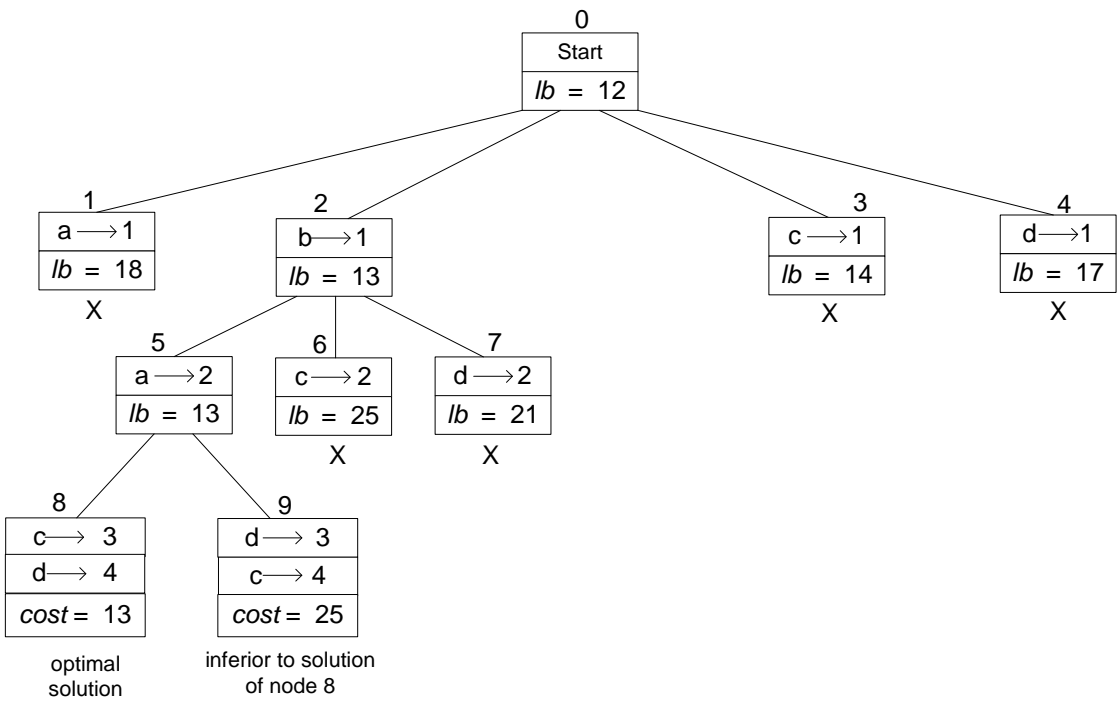

Here is the state-space tree in question:

The optimal assignment is $b \to 1$, $a \to 2$, $c \to 3$, $d \to 4$.

3. a. An $n \times n$ matrix whose elements are all the same is one such example.

   b. In the best case, the state-space tree will have just one node developed on each of its levels. Accordingly, the total number of nodes will be

$$1 + n + (n-1) + \cdots + 2 = \frac{n(n+1)}{2}.$$

4. n/a

5. The instance in question is specified by the following table, in which the items are listed in nonincreasing order of their value-to-weight ratios:

item	weight	value	
1	10	\$100	
2	7	\$63	$W = 16$
3	8	\$56	
4	4	\$12	

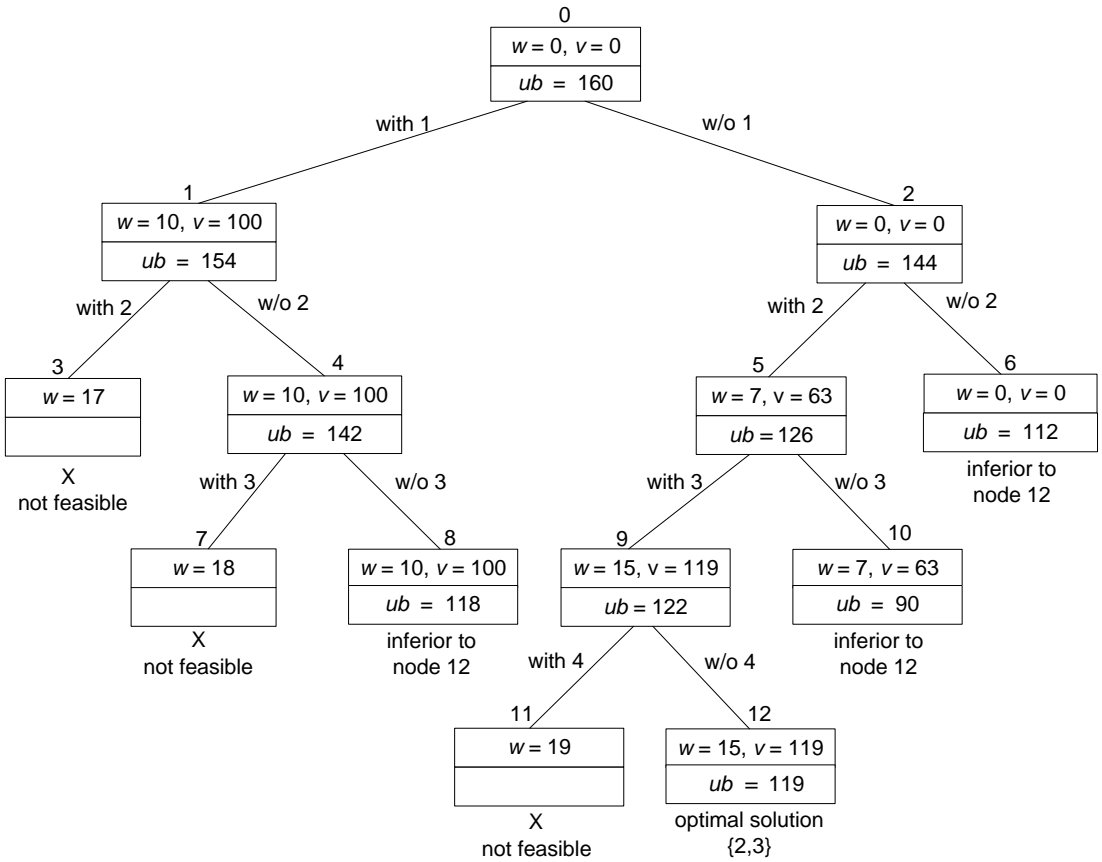

Here is the state-space tree of the best-first branch-and-bound algorithm with the simple bounding function indicated in the section:

The found optimal solution is {item 2, item 3} of value \$119.

6. a. We assume that the items are sorted in nonincreasing order of their efficiencies: $v_1/w_1 \geq \cdots \geq v_n/w_n$ and, hence, new items are added in this order. Consider a subset $S = \{\text{item } i_1, \ldots, \text{ item } i_k\}$ represented by a node in a branch-and-bound tree; the total weight and value of the items in S are $w(S) = w_{i_1} + \cdots + w_{i_k}$ and $v(S) = v_{i_1} + \cdots + v_{i_k}$, respectively. We can compute the upper bound $Ub(S)$ on the value of any subset that can be obtained by adding items to S as follows. We'll add to $v(S)$ the consecutive values of the items not included in S as long as the total weight doesn't exceed the knapsack's capacity. If we do encounter an item that violates this requirement, we'll determine its fraction needed to fill the knapsack to full capacity and use the product of this fraction and that item's efficiency as the last addend in computing $Ub(S)$. For example, for the instance of Problem 5, the upper bound for the root of the tree will be computed as follows: $Ub = 100 + (6/7)63 = 154$.

b.

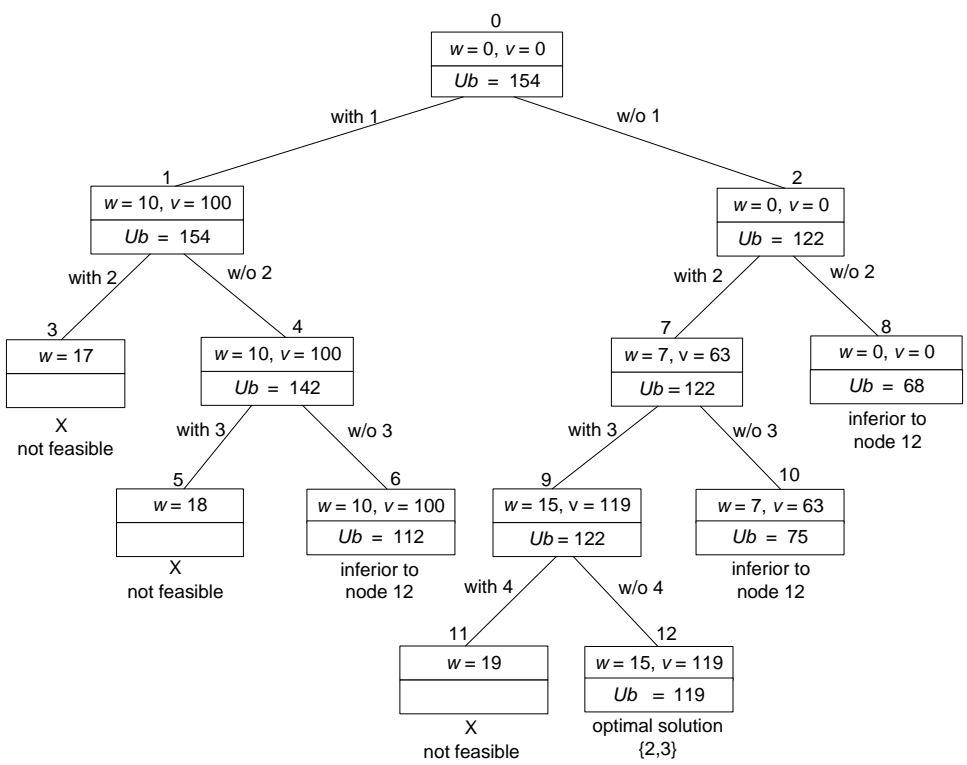

The instance is specified by the following data

item	weight	value
1	10	\$100
2	7	\$63
3	8	\$56
4	4	\$12

$W = 16$

The found optimal solution is {item 2, item 3} of value \$119.

7. n/a

8. a. Any Hamiltonian circuit must have exactly two edges incident with each vertex of the graph: one for leaving the vertex and the other for entering it. The length of the edge leaving the ith vertex, $i = 1, 2, ...n$, is given by some nondiagonal element $D[i, j]$ in the ith row of the distance matrix. The length of the entering edge is given by some nondiagonal element $D[j', i]$ in the ith column of the distance matrix, which is not symmetric to the element in the ith row ($j' \neq j$) because the two edges must be distinct; this element is equal to some other element $D[i, j']$ in the ith row of the symmetric distance matrix. Hence, for any Hamiltonian circuit, the sum of the lengths of two edges incident with the ith vertex must be greater than or equal to s_i, the sum of the two smallest elements (not on the main diagonal of the matrix) in the ith row . Summing up these inequalities for all n vertices yields $2l \geq s$, where l is the length of any tour. Since l must be an integer if all the distances are integers, $l \geq \lceil s/2 \rceil$, which proves the assertion.

   b. Redefine s_i as the sum of the smallest element in the ith row and the smallest element in the ith column (neither on the main diagonal of the matrix).

9.

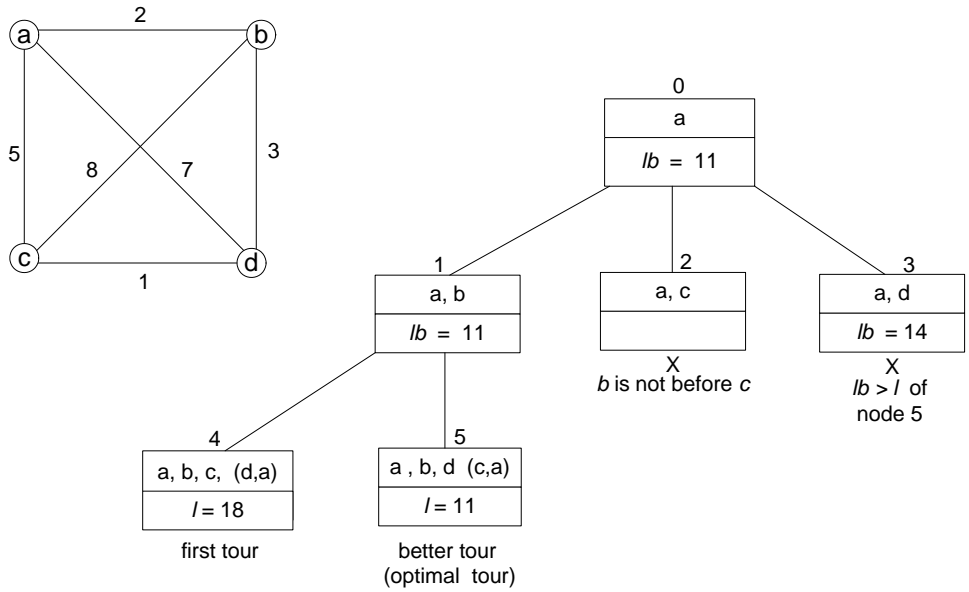

Without loss of generality, we'll consider a as the starting vertex and

ignore the tours in which c is visited before b.

The found optimal tour is a, b, d, c, a of length 11.

10. n/a

Exercises 12.3

1. a. Apply the nearest-neighbor algorithm to the instance defined by the distance matrix below. Start the algorithm at the first city, assuming that the cities are numbered from 1 to 5.

$$\begin{bmatrix} 0 & 14 & 4 & 10 & \infty \\ 14 & 0 & 5 & 8 & 7 \\ 4 & 5 & 0 & 9 & 16 \\ 10 & 8 & 9 & 0 & 32 \\ \infty & 7 & 16 & 32 & 0 \end{bmatrix}$$

   b. Compute the accuracy ratio of this approximate solution.

2. a. Write a pseudocode for the nearest-neighbor algorithm. Assume that its input is given by an $n \times n$ distance matrix.

   b. What is the time efficiency of the nearest-neighbor algorithm?

3. Apply the twice-around-the-tree algorithm to the graph in Figure 12.11a with a walk around the minimum spanning tree that starts at the same vertex a but differs from the walk in Figure 12.11b. Is the length of the obtained tour the same as the length of the tour in Figure 12.11b?

4. ▷ Prove that making a shortcut of the kind used by the twice-around-the-tree algorithm cannot increase the tour's length in an Euclidean graph.

5. What is the time efficiency class of the greedy algorithm for the knapsack problem?

6. ▶ Prove that the performance ratio R_A of the enhanced greedy algorithm for the knapsack problem is equal to 2.

7. Consider the greedy algorithm for the bin-packing problem, which is called the ***first-fit*** (FF) ***algorithm***: place each of the items in the order given into the first bin the item fits in; when there are no such bins, place the item in a new bin and add this bin to the end of the bin list.

   a. Apply FF to the instance

$$s_1 = 0.4, \quad s_2 = 0.7, \quad s_3 = 0.2, \quad s_4 = 0.1, \quad s_5 = 0.5$$

   and determine whether the solution obtained is optimal.

   b. Determine the worst-case time efficiency of FF.

   c.▶ Prove that FF is a 2-approximation algorithm.

8. The ***first-fit decreasing*** (*FFD*) approximation algorithm for the bin packing problem starts by sorting the items in nonincreasing order of their sizes and then acts as the first-fit algorithm.

   a. Apply *FFD* to the instance

   $$s_1 = 0.4, \quad s_2 = 0.7, \quad s_3 = 0.2, \quad s_4 = 0.1, \quad s_5 = 0.5$$

   and determine whether the solution obtained is optimal.

   b. Does *FFD* always yield an optimal solution? Justify your answer.

   c.▶ Prove that *FFD* is a 1.5-approximation algorithm.

   d. Run an experiment to determine which of the two algorithms—*FF* or *FFD*—yields more accurate approximations on a random sample of the problem's instances.

9. a.▷ Design a simple 2-approximation algorithm for finding the ***minimum vertex cover*** (the vertex cover with the smallest number of vertices) in a given graph.

   b.▶ Consider the following approximation algorithm for finding the ***maximum independent set*** (the independent set with the largest number of vertices) in a given graph. Apply the 2-approximation algorithm of part a and output all the vertices that are not in the obtained vertex cover. Can we claim that this algorithm is a 2-approximation algorithm, too?

10. a. Design a polynomial-time greedy algorithm for the graph-coloring problem.

    b. Show that the performance ratio of your approximation algorithm is infinitely large.

Hints to Exercises 12.3

1. a. Start by marking the first column of the matrix and finding the smallest element in the first row and an unmarked column.

   b. You will have to find an optimal solution by exhaustive search as explained in Section 3.4.

2. a. The simplest approach is to mark matrix columns that correspond to visited cities. Alternatively, you can maintain a linked list of unvisited cities.

   b. Following the standard plan for analyzing algorithm efficiency should pose no difficulty (and yield the same result for either of the two options mentioned in the hint to part a).

3. Do the walk in the clockwise direction.

4. Extend the triangle inequality to the case of $k \geq 1$ intermediate vertices and prove its validity by mathematical induction.

5. First, determine the time efficiency of each of the three steps of the algorithm.

6. You will have to prove two facts:

   i. $f(s^*) \leq 2f(s_a)$ for any instance of the knapsack problem, where $f(s_a)$ is the value of the approximate solution obtained by the enhanced greedy algorithm and $f(s^*)$ is the optimal value of the exact solution for the same instance.

   ii. The smallest constant for which the assertion above is true is 2.

   In order to prove i, use the value of the optimal solution to the continuous version of the problem and its relationship to the value of the approximate solution. In order to prove ii, find a family of three-item instances that prove the point (two of them can be of weight $W/2$ and the third one can be of a weight slightly more than $W/2$).

7. a. Trace the algorithm on the instance given and then answer the question whether you can put the same items in fewer bins.

   b. What is the basic operation of this algorithm? What inputs make the algorithm run the longest?

   c. Prove first the inequality

$$B_{FF} < 2\sum_{i=1}^{n} s_i \quad \text{for any instance with } B_{FF} > 1,$$

where B_{FF} is the number of bins obtained by applying the first-fit (FF) algorithm to an instance with sizes $s_1, s_2, ..., s_n$. To prove it, take advantage of the fact that there can be no more than one bin that is half full or less.

8. a. Trace the algorithm on the instance given and then answer the question whether you can put the same items in fewer bins.

   b. You can answer the question either with a theoretical argument or by providing a counterexample.

   c. Take advantage of the two following properties:

   i. All the items placed by FFD in extra bins, i.e., bins after the first B^* ones, have size at most 1/3.

   ii. The total number of items placed in extra bins is at most $B^* - 1$. (B^* is the optimal number of bins.)

   d. This task has two versions of dramatically different levels of difficulty. What are they?

9. a. One such algorithm is based on the idea similar to that of the source removal algorithm for the transitive closure except that it starts with an arbitrary edge of the graph.

   b. Recall our warning that polynomial-time equivalence of solving NP-hard problems exactly does not imply the same for their approximate solving.

10. a. Color the vertices without introducing new colors unnecessarily.

    b. Find a sequence of graphs G_n for which the ratio

$$\frac{\varkappa_a(G_n)}{\varkappa^*(G_n)}$$

(where $\varkappa_a(G_n)$ and $\varkappa^*(G_n)$ are the number of colors obtained by the greedy algorithm and the minimum number of colors, respectively) can be made as large as we wish.

Solutions to Exercises 12.3

1. a. The nearest-neighbor algorithm yields the tour $1-3-2-5-4-1$ of length 58.

   b. To compute the accuracy ratio, we'll have to find the length of the optimal tour for the instance given by the distance matrix

$$\begin{bmatrix} 0 & 14 & 4 & 10 & \infty \\ 14 & 0 & 5 & 8 & 7 \\ 4 & 5 & 0 & 9 & 16 \\ 10 & 8 & 9 & 0 & 32 \\ \infty & 7 & 16 & 32 & 0 \end{bmatrix}$$

   Generating all the finite-length tours that start and end at city 1 and visit city 2 before city 3 (see Section 3.4) yields the following:

   $1-2-3-5-4-1$ of length 77
   $1-2-4-5-3-1$ of length 74
   $1-2-5-3-4-1$ of length 56
   $1-2-5-4-3-1$ of length 66
   $1-4-2-5-3-1$ of length 45
   $1-4-5-2-3-1$ of length 58,

   with the tour $1-4-2-5-3-1$ of length 45 being optimal. Hence, the accuracy ratio of the approximate solution obtained by the nearest-neighbor algorithm is

$$r(s_a) = \frac{f(s_a)}{f(s^*)} = \frac{58}{45} \approx 1.29.$$

2. a. This is a pseudocode of a straightforward implementation.

```
Algorithm NearestNeighbor(D[1..n, 1..n], s)
//Implements the nearest-neighbor heuristic for the TSP
//Input: A matrix D[1..n, 1..n] of intercity distances and
//       an index s of the starting city
//Output: A list Tour of the vertices composing the tour obtained
for i ← 1 to n do Visited[i] ← false
initialize a list Tour with s
Visited[s] ← true
current ← s
for i ← 2 to n do
    find column j with smallest element in row current & unmarked col.
    current ← j
    Visited[j] ← true
    add j to the end of list Tour
```

add s to the end of list $Tour$
return $Tour$

b. With either implementation (see the hint), the algorithm's time efficiency is in $\Theta(n^2)$.

3. The tour in question is *a, b, d, e, c, a* of length 38, which is not the same as the length of the tour based on the counter-clockwise walk around the minimum spanning tree.

4. The assertion in question follows immediately from the following generalization of the triangle inequality. If distances satisfy the triangle inequality, then they also satisfy its extension to an arbitrary positive number k of intermediate cities:

$$d[i,j] \leq d[i,m_1] + d[m_1,m_2] + ... + d[m_{k-1},m_k] + d[m_k,j].$$

We will prove this by mathematical induction. The basis case of $k = 1$ is the triangle inequality itself:

$$d[i,j] \leq d[i,m_1] + d[m_1,j].$$

For the general case, we assume that for any two cities i and j and any set of $k \geq 1$ cities $m_1, m_2, ..., m_k$

$$d[i,j] \leq d[i,m_1] + d[m_1,m_2] + ... + d[m_{k-1},m_k] + d[m_k,j]$$

to prove that for any two cities i and j and any set of $k+1$ cities $m_1, m_2, ..., m_{k+1}$

$$d[i,j] \leq d[i,m_1] + d[m_1,m_2] + ... + d[m_k,m_{k+1}] + d[m_{k+1},j].$$

Indeed, by the triangle inequality applied to m_k, j, and one intermediate city m_{k+1}, we obtain

$$d[m_k,j] \leq d[m_k,m_{k+1}] + d[m_{k+1},j].$$

Replacing $d[m_k,j]$ in the inductive assumption by $d[m_k,m_{k+1}]+d[m_{k+1},j]$ yields the inequality we wanted to prove.

5. Computing n value-to-weight ratios is in $\Theta(n)$. The time efficiency of sorting depends on the sorting algorithm used: it's in $O(n^2)$ for elementary sorting algorithms and in $O(n \log n)$ for advanced sorting algorithms such as mergesort. The third step is in $O(n)$. Hence, the running time of the entire algorithm will be dominated by the sorting step and will be in $\Theta(n) + O(n \log n) + O(n) = O(n \log n)$, provided an efficient sorting algorithm is used.

6. i. Let us prove that

$$f(s^*) \leq 2f(s_a)$$

for any instance of the knapsack problem, where $f(s_a)$ is the value of the approximate solution obtained by the enhanced greedy algorithm and $f(s^*)$ is the optimal value of the exact solution for the same instance. In the trivial case when all the items fit into the knapsack, $f(s_a) = f(s^*)$ and the inequality obviously holds. Let I be a nontrivial instance. We can assume without loss of generality that the items are numbered in nonincreasing order of their efficiency (i.e., value to weight) ratios, that each of them fits into the knapsack, and that the item of the largest value has index m. Let s^* be the exact optimal solution for this discrete instance I and let k be the index of the first item that does not fit into the knapsack. Let c^* be the (exact) solution to the continuous counterpart of instance I. We have the following upper estimate for $f(s^*)$:

$$f(s^*) \leq f(c^*) < \sum_{i=1}^{k-1} v_i + v_k \leq f(s_a) + v_m \leq f(s_a) + f(s_a) = 2f(s_a).$$

ii. Consider, for example, the family of instances defined as follows:

item	*weight*	*value*	$\frac{value}{weight}$
1	$(W+1)/2$	$(W+2)/2$	>1
2	$W/2$	$W/2$	1
3	$W/2$	$W/2$	1

with the knapsack's capacity $W \geq 2$, which will serve as the family's parameter.

The optimal solution s^* to any instance of this family is {item 2, item 3} of value W. The approximate solution s_a obtained by the enhanced greedy algorithm is {item 1} of value $(W+2)/2$. Hence,

$$\frac{f(s^*)}{f(s_a)} = \frac{W}{(W+2)/2} = \frac{2}{1+2/W},$$

which can be made as close to 2 as we wish by making W sufficiently large.

7. a. The first-fit algorithm places items 1, 3, and 4 into the first bin, item 2 into the second bin, and item 5 into the third bin. This solution is not optimal because it's inferior to the solution that places items 1 and 5 into one bin and items 2, 3, and 4 into the other. The latter solution is optimal because the two bins is the smallest number possible since $\sum_{i=1}^{5} s_i > 1$ and hence all the items cannot fit into a single bin.

b. The basis operation is to check whether the current item fits into a particular bin. (It can be done in constant time if the amount of remaining space is maintained for each started bin.) The worst-case input will force the algorithm to check all $i-1$ started bins when placing the ith item for $i = 2, ..., n$. For example, this will happen for any input with items of the same size that is greater than 0.5. Hence, the worst-case efficiency of the first-fit is quadratic because

$$\sum_{i=1}^{n}(i-1) = \frac{(n-1)n}{2} \in \Theta(n^2).$$

(Note: If we don't assume that the size of each input item doesn't exceed the bin's capacity, the algorithm will have to make i comparisons on its ith iteration in the worst case. This will not change the worst-case efficiency class of the algorithm since $\sum_{i=1}^{n} i = n(n+1)/2 \in \Theta(n^2)$.)

c. Obviously, FF is a polynomial time algorithm. We'll prove first that for any instance of the problem that requires more than one bin (i.e., $\sum_{i=1}^{n} s_i > 1$),

$$B_{FF} < 2\sum_{i=1}^{n} s_i,$$

where B_{FF} is the number of bins in the approximate solution obtained by the first-fit (FF) algorithm. In any solution obtained by this algorithm, there are no more than one bin that is half full or less, i.e., $S_k \le 0.5$, where S_k is the sum of the sizes of the items that go into bin k, $k = 1, 2, ..., B_{FF}$. (Indeed, if there were more that one such bin, the algorithm would've placed all the items in the later-filled bin of the two into the earlier-filled one at the latest.) Let $\tilde{k}$ be the index of the bin in the solution with the smallest sum of the item sizes in it and let $\bar{k}$ be the index of any other bin in the solution. (Since $\sum_{i=1}^{n} s_i > 1$, such other bin must exist.) The sum S of the sizes of the items in these two bins must exceed 1. Therefore, we have the following:

$$\sum_{i=1}^{n} s_i = \sum_{k=1}^{B_{FF}} S_k = \sum_{k=1,\ k\neq\tilde{k},\ k\neq\bar{k}}^{B_{FF}} S_k + S > 0.5(B_{FF}-2)+1 = 0.5B_{FF},$$

which proves the inequality $B_{FF} < 2\sum_{i=1}^{n} s_i$. Combining this with the obvious observation that $\sum_{i=1}^{n} s_i \le B^*$, we obtain

$$B_{FF} < 2\sum_{i=1}^{n} s_i \le 2B^*.$$

For the trivial case of $\sum_{i=1}^{n} s_i \le 1$, FF puts all the items in the first bin, and hence $B_{FF} = B^* < 2B^*$ as well.

Note: The best (and tight) bound for the first fit is

$$B_{FF} \leq \lceil 1.7B^* \rceil \text{ for all inputs.}$$

(See the survey by Coffman et al. in "Approximation Algorithms for *NP*-hard Problems," edited by D.S. Hochbaum, PWS Publishing, 1995.)

8. a. The first-fit decreasing algorithm (*FFD*) places items of sizes 0.7, 0.2, and 0.1 in the first bin and items of sizes 0.5 and 0.4 in the second one. Since $B^* \geq \lceil \sum_{i=1}^{5} s_i \rceil = 2$, at least two bins are necessary, making the solution obtained by *FFD* optimal.

   b. The answer is no: if it did, *FFD* would be a polynomial time algorithm that solves this *NP*-hard problem. Here is one counterexample:

$$s_1 = 0.5, \quad s_2 = 0.4, \quad s_3 = 0.3, \quad s_4 = 0.3, \quad s_5 = 0.25, \quad s_6 = 0.25.$$

   (*FFD* yields a solution with 3 bins while the optimal number of bins is 2.)

   c. Obviously, *FFD* is a polynomial time algorithm. If *FFD* yields B_{FFD} bins while the optimal number of bins is B^*, we know from the properties quoted in the hint that the number of items in the extra bins is at most $B^* - 1$, with each of the items be of size at most 1/3. Therefore the total number of extra bins is at most $\lceil (B^* - 1)/3 \rceil$, and we have the following upper bound on the approximation's accuracy ratio:

$$B_{FFD} \leq B^* + \lceil (B^* - 1)/3 \rceil \leq B^* + \frac{B^* + 1}{3}.$$

   (You can check the validity of the last replacement of $\lceil (B^* - 1)/3 \rceil$ by $(B^* + 1)/3$ by considering separately three cases: $B^* = 3i$, $B^* = 3i + 1$, and $B^* = 3i + 2$.). Finally,

$$B^* + \frac{B^* + 1}{3} = (\frac{4}{3} + \frac{1}{3B^*})B^* \leq (\frac{4}{3} + \frac{1}{3 \cdot 2})B^* = 1.5B^*.$$

   (We used the observation that when $B^* \geq 2$, $\frac{1}{3B^*}$ is the largest when $B^* = 2$. When $B^* = 1$, *FFD* yields an exact solution, and the inequality $B_{FFD} \leq 1.5B^*$ checks out directly.)

   d. Note the two versions of this task. The easy one would simply compare which of the two greedy algorithms yields a more accurate solution more often. It is easy because, in this form, one doesn't need to know the optimal number of bins in a generated instance. The much more difficult version is to compare the average accuracy of the two approximation algorithms, which would require information about the optimal number of bins in each of the generated instances.

9. a. Initialize the vertex cover to the empty set. Repeat the following until no edges are left: select an arbitrary edge, add both its endpoints to the vertex cover, and remove from the graph all the edges incident with either of these two endpoint vertices.

   Let $L = e_1, e_2, ..., e_k$ be the list of edges chosen by the algorithm. The number of vertices in the vertex cover the algorithm returns, $|VC_a|$, is $2k$. Since no two edges in L have a common vertex, a minimum vertex cover of the graph must include at least one endpoint of each edge in L; therefore the number of vertices in it, $|VC^*|$, is at least k. Hence $|VC_a| \leq 2|VC^*|$.

   b.

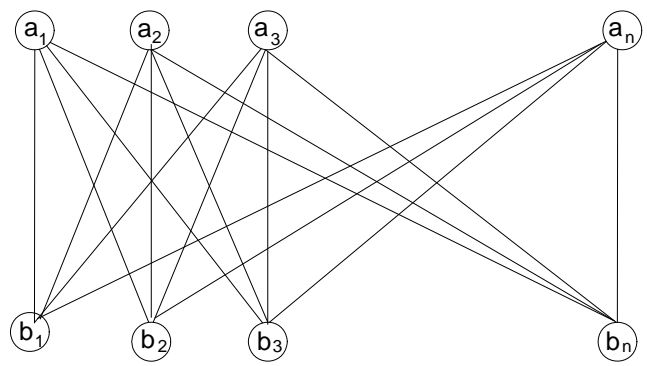

No. Consider, for example, the complete bipartite graph $K_{n,n}$ with vertices a_1, b_1, ..., a_n, b_n:

   Selecting edges (a_i, b_i), $i = 1, 2, ..., n$, in the 2-approximation vertex-cover algorithm of part a, yields the vertex cover with $2n$ vertices and hence 0 independent vertices. The maximum independent set has, in fact, n vertices (all a vertices or all b vertices).

10. a. The simplest greedy heuristic, called *sequential coloring*, is to color a vertex in the first available color, i.e., the first color not used for coloring any vertex adjacent to it. (Vertices are colored in the order given by the graph's data structure.)

```
Algorithm SC(G)
//Implements sequential coloring of a given graph
//Input: A graph G = ⟨V, E⟩
//Output: An array Color of numeric colors assigned to the vertices
for i ← 1 to |V| do
    Color[i] = 0  //0 signifies no color
for i ← 1 to |V| do
    c ← 1
    while Color[i] = 0 do
        if no vertex adjacent to v_i has color c
```

$Color[i] \leftarrow c$
else $c \leftarrow c + 1$
return $Color$

The algorithm's time efficiency is clearly in $O(|V|^3)$ because for each of the $|V|$ vertices, the algorithm checks no more than $|V|$ colors for up to $O(|V|)$ vertices adjacent to it.

b.

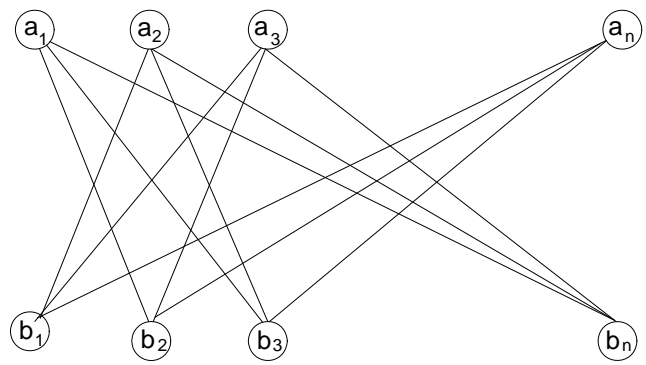

Consider the following sequence of graphs G_n with $2n$ vertices specified in the order a_1, b_1, ..., a_n, b_n:

The smallest number of colors is 2 (color all the a_i's with color 1 and all the b_i's with color 2). The sequential coloring yields n colors: one for each pair of vertices a_i and b_i. Hence, for this sequence of graphs,

$$\frac{\varkappa_a(G_n)}{\varkappa^*(G_n)} = \frac{n}{2},$$

which is not bounded above.

Exercises 12.4

1. a. Find on the Internet or in your library a procedure for finding a real root of the general cubic equation $ax^3 + bx^2 + cx + d = 0$ with real coefficients.

   b. What general algorithm design technique is it based on?

2. Indicate how many roots each of the following equations has.

   a. $xe^x - 1 = 0$ b. $x - \ln x = 0$ c. $x \sin x - 1 = 0$

3. a. Prove that if $p(x)$ is a polynomial of an odd degree, then it must have at least one real root.

   b. Prove that if x_0 is a root of an n-degree polynomial $p(x)$, the polynomial can be factored into
   $$p(x) = (x - x_0)q(x),$$
   where $q(x)$ is a polynomial of degree $n-1$. Explain what significance this theorem has for finding the roots of a polynomial.

   c. Prove that if x_0 is a root of an n-degree polynomial $p(x)$, then
   $$p'(x_0) = q(x_0),$$
   where $q(x)$ is the quotient of the division of $p(x)$ by $x - x_0$.

4. Prove inequality (12.7).

5. Apply the bisection method to find the root of the equation
   $$x^3 + x - 1 = 0$$
   with an absolute error smaller than 10^{-2}.

6. Derive formula (12.10) underlying the method of false position.

7. Apply the method of false position to find the root of the equation
   $$x^3 + x - 1 = 0$$
   with an absolute error smaller than 10^{-2}.

8. Derive formula (12.11) underlying Newton's method.

9. Apply Newton's method to find the root of the equation
   $$x^3 + x - 1 = 0$$
   with an absolute error smaller than 10^{-2}

10. Give an example that shows that the approximation sequence of Newton's method may diverge.

11. *Gobbling goat* A grassy field is in the shape of a circle of radius 100ft. A goat is attached by a rope to a hook at a fixed point of the field's border. How long should the rope be to let the goat reach only half of the grass in the field?

Hints to Exercises 12.4

1. It might help your search to know that the solution was first published by Italian Renaissance mathematician Girolamo Cardano.

2. You can answer these questions without using calculus or a sophisticated calculator by representing equations in the form $f_1(x) = f_2(x)$ and graphing functions $f_1(x)$ and $f_2(x)$.

3. a. Use the property underlying the bisection method.

   b. Use the definition of division of polynomial $p(x)$ by $x - x_0$, i.e., the equality
   $$p(x) = q(x)(x - x_0) + r$$
   where x_0 is a root of $p(x)$, $q(x)$ and r are the quotient and remainder of this division, respectively.

   c. Differentiate both sides of the equality given in part (b) and substitute x_0 in the result.

4. Use the fact that $|x_n - x^*|$ is the distance between x_n, the middle of interval $[a_n, b_n]$, and root x^*.

5. Sketch the graph to determine a general location of the root and choose an initial interval bracketing it. Use an appropriate inequality given in Section 12.4 to determine the smallest number of iterations required. Perform the iterations of the algorithm as it is done for the example in the section.

6. Write an equation of the line through the points $(a_n, f(a_n))$ and $(b_n, f(b_n))$ and find its x-intercept.

7. See the example given in the section. As a stopping criterion, you may use either the length of interval $[a_n, b_n]$ or inequality (12.12).

8. Write an equation of the tangent line to the graph of the function at $(x_n, f(x_n))$ and find its x-intercept.

9. See the example given in the section. Of course, you may start with a different x_0 than the one used in that example.

10. Consider, for example, $f(x) = \sqrt[3]{x}$.

11. Derive an equation for the area in question and then solve it by using one of the methods discussed in the section.

Solutions to Exercises 12.4

1. a. Here is a solution as described at http://www.sosmath.com/algebra/factor/fac11/fac11.html:

   First, substitute $x = y - b/3a$ to reduce the general cubic equation

   $$ax^3 + bx^2 + cx + d = 0$$

   to the "depressed" cubic equation

   $$y^3 + Ay = B.$$

   Then solve the system

   $$\begin{aligned} 3st &= A \\ s^3 - t^3 &= B \end{aligned}$$

   by substituting $s = A/3t$ into the second equation to get the "tri-quadratic" equation for t

   $$t^6 + Bt^3 - \frac{A^3}{27} = 0.$$

   (The last equation can be solved as a quadratic equation after substitution $u = t^3$.) Finally,

   $$y = s - t$$

   yields the y's value, from which we get the root as

   $$x = y - b/3a.$$

   b. Transform-and-conquer.

2. a. Equation $xe^x - 1 = 0$ is equivalent to $e^x = 1/x$. The graphs of $f_1(x) = e^x$ and $f_2(x) = 1/x$ clearly have a single common point between 0 and 1.

   b. Equation $x - \ln x = 0$ is equivalent to $x = \ln x$, and the graphs of $f_1(x) = x$ and $f_2(x) = \ln x$ clearly don't intersect.

   c. Equation $x \sin x - 1 = 0$ is equivalent to $\sin x = 1/x$, and the graphs of $f_1(x) = \sin x$ and $f_2(x) = 1/x$ clearly intersect at infinitely many points.

3. a. For a polynomial $p(x) = a_n x^n + a_{n-1}x^{n-1} + ... + a_0$ of an odd degree, where $a_n > 0$,

   $$\lim_{x \to -\infty} p(x) = -\infty \quad \text{and} \quad \lim_{x \to +\infty} p(x) = +\infty.$$

Therefore there exist real numbers a and b, $a < b$, such that $p(a) < 0$ and $p(b) > 0$. In addition, any polynomial is a continuous function everywhere. Hence, by the theorem mentioned in conjunction with the bisection method, $p(x)$ must have a root between a and b.
The case of $a_n < 0$ is reduced to the one with the positive coefficient by considering $-p(x)$.

b. By definition of division of $p(x)$ by $x - x_0$, where x_0 is a root of $p(x)$,

$$p(x) = q(x)(x - x_0) + r,$$

where $q(x)$ and r are the quotient and remainder of this division, respectively. Substituting x_0 for x into the above equation and taking into account that $p(x_0) = 0$ proves that remainder r is equal to 0:

$$p(x_0) = r = 0.$$

Hence,

$$p(x) = q(x)(x - x_0).$$

This implies that if one root of an n-degree polynomial $p(x)$ is known, the other roots can be found by solving

$$q(x) = 0,$$

where $q(x)$—the quotient of the division of $p(x)$ by $x - x_0$ (x_0 is a known root)—is a polynomial of degree $n - 1$.

c. Differentiating both hand sides of equality

$$p(x) = q(x)(x - x_0)$$

yields

$$p'(x) = q'(x)(x - x_0) + q(x).$$

Substituting x_0 for x results in

$$p'(x_0) = q'(x_0)(x_0 - x_0) + q(x_0) = q(x_0).$$

4. Since x_n is the middle point of interval $[a_n, b_n]$, its distance to any point within that interval, including root x^*, cannot exceed the interval's half length, which is $(b_n - a_n)/2$. That is

$$|x_n - x^*| \leq \frac{b_n - a_n}{2} \text{ for } n = 1, 2, ...$$

But the length of the intervals $[a_n, b_n]$ is halved on each iteration. Hence,

$$b_n - a_n = \frac{b_{n-1} - a_{n-1}}{2} = \frac{b_{n-2} - a_{n-2}}{2^2} = ... = \frac{b_1 - a_1}{2^{n-1}}.$$

(Use mathematical induction, if you prefer a more formal proof.) Thus,

$$\frac{b_n - a_n}{2} = \frac{b_1 - a_1}{2^n}.$$

Substituting this in the inequality above yields

$$|x_n - x^*| \leq \frac{b_1 - a_1}{2^n} \quad \text{for } n = 1, 2, ...$$

5. The graph of $f(x) = x^3 + x - 1$ makes it obvious that this polynomial has a single real root that lies in the interval $0 < x < 1$. (It also follows from the fact that this polynomial has an odd degree and its derivative is positive for every x.) Solving inequality (12.8) with $a = 0$, $b = 1$, and $\epsilon = 10^{-2}$, i.e.,

$$n > \log_2 \frac{1 - 0}{10^{-2}},$$

yields $n \geq 7$. The following table contains the results of the first seven iterations of the bisection method:

n	a_n	b_n	x_n	$f(x_n)$
1	0.0-	1.0+	0.5	-0.375
2	0.5-	1.0+	0.75	0.171875
3	0.5-	0.75+	0.625	-0.130859
4	0.625-	0.75+	0.6875	0.012451
5	0.625-	0.6875+	0.65625	-0.061127
6	0.65625-	0.6875+	0.671875	-0.024830
7	0.671875-	0.6875+	0.6796875	-0.006314

Thus, the obtained approximation is $x_7 = 0.6796875$.

6. Substituting $(a_n, f(a_n))$ and $(b_n, f(b_n))$, the two given points, into the standard straight-line equation

$$y - y_1 = \frac{y_2 - y_1}{x_2 - x_1}(x - x_1),$$

we obtain

$$y - f(a_n) = \frac{f(b_n) - f(a_n)}{b_n - a_n}(x - a_n).$$

Setting y to 0 to find the line's x-intercept, we obtain the following equation for x_n

$$-f(a_n) = \frac{f(b_n) - f(a_n)}{b_n - a_n}(x_n - a_n).$$

Solving for x_n yields

$$x_n = a_n - \frac{f(a_n)(b_n - a_n)}{f(b_n) - f(a_n)},$$

or, after standard algebraic simplifications,

$$x_n = \frac{a_n f(b_n) - f(a_n) b_n}{f(b_n) - f(a_n)},$$

which is the formula for the approximation sequence of the method of false position.

7. For $f(x) = x^3 + x - 1$,

$$f'(x) = 3x^2 + 1 \geq 1 \text{ for every } x.$$

Hence, according to inequality (12.12), we can stop the iterations as soon as

$$|x_n - x^*| \leq |f(x_n)| < 10^{-2}.$$

The following table contains the results of the first four iterations of the method of false position:

n	a_n	b_n	x_n	$f(x_n)$
1	0.0-	1.0+	0.5	-0.375
2	0.5-	1.0+	0.636364	-0.105935
3	0.636364-	1.0+	0.671196	-0.026428
4	0.671196-	1.0+	0.679662	-0.006375

Thus, the obtained approximation is $x_4 = 0.679662$.

8. Using the standard equation for the tangent line to the graph of the function $f(x)$ at $(x_n, f(x_n))$, we obtain

$$y - f(x_n) = f'(x_n)(x - x_n).$$

Setting y to 0 to find its x-intercept, which is x_{n+1} of Newton's method, yields

$$-f(x_n) = f'(x_n)(x_{n+1} - x_n).$$

Solving for x_{n+1} yields, if $f'(x_n) \neq 0$,

$$x_{n+1} = x_n - \frac{f(x_n)}{f'(x_n)},$$

which is the formula for the approximation sequence of Newton's method.

9. For $f(x) = x^3 + x - 1$,

$$f'(x) = 3x^2 + 1 \geq 1 \text{ for every } x.$$

Hence, according to inequality (12.12), we can stop the iterations as soon as

$$|x_n - x^*| \leq |f(x_n)| < 10^{-2}.$$

The following table contains the results of the first two iterations of Newton's method, with $x_0 = 1$:

n	x_n	x_{n+1}	$f(x_n)$
0	1.0	0.75	0.171875
1	0.75	0.686047	0.008941

Thus, the obtained approximation is $x_2 = 0.686047$.

10. Equation $\sqrt[3]{x} = 0$ has $x = 0$ as its only root. Using the geometric interpretation of Newton's method, it is easy to see that the approximation sequence (the x-intercepts of the tangent lines) diverges for any initial approximation $x_0 \neq 0$. Here is a formal proof of this fact. The approximation sequence of Newton's method is given by the formula

$$x_{n+1} = x_n - \frac{f(x_n)}{f'(x_n)} = x_n - \frac{x_n^{1/3}}{\frac{1}{3}x_n^{-2/3}} = x_n - 3x_n = -2x_n.$$

This equality means that if $x_0 \neq 0$, each next approximation x_{n+1} is twice as far from 0, the equation's root, as its predecessor x_n. Hence, sequence $\{x_n\}$ diverges for any initial approximation $x_0 \neq 0$.

11. You can find a solution to this classic puzzle at http://plus.maths.org/issue9/puzzle/solution.html (retrieved Nov. 24, 2011).