Leaning Module

3D Shape Book Leaning: AR

Scan me for the link:

https://johnbenedictcastillo.github.io/bscsA/delossantos-blando/

Creator:

Blando, Raiven E.
Delossantos, Joann T.

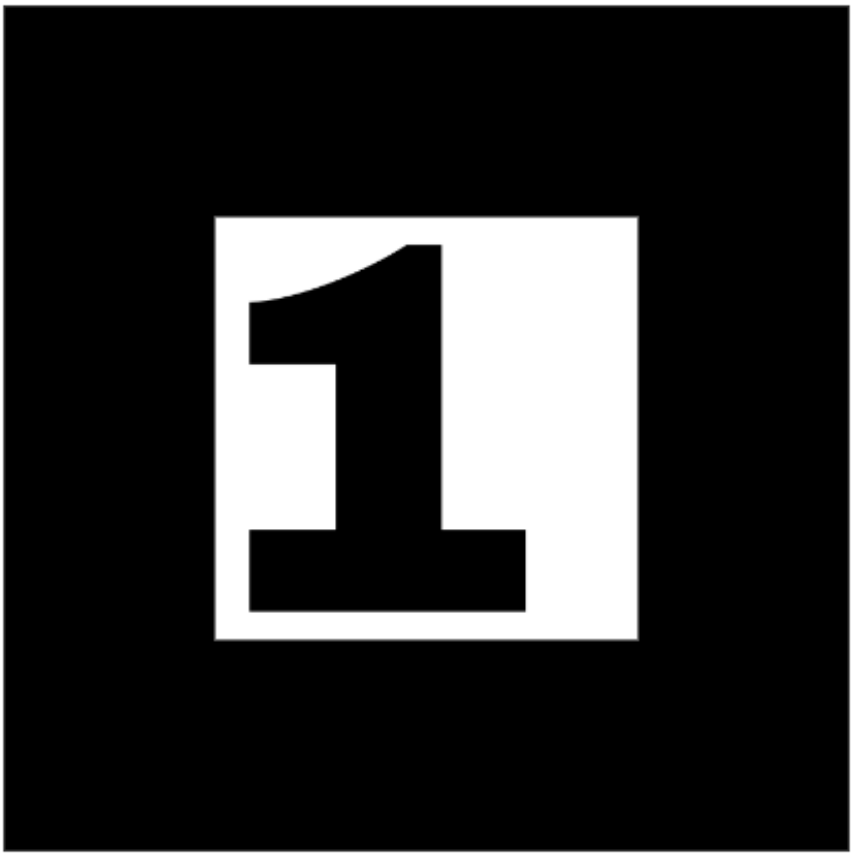

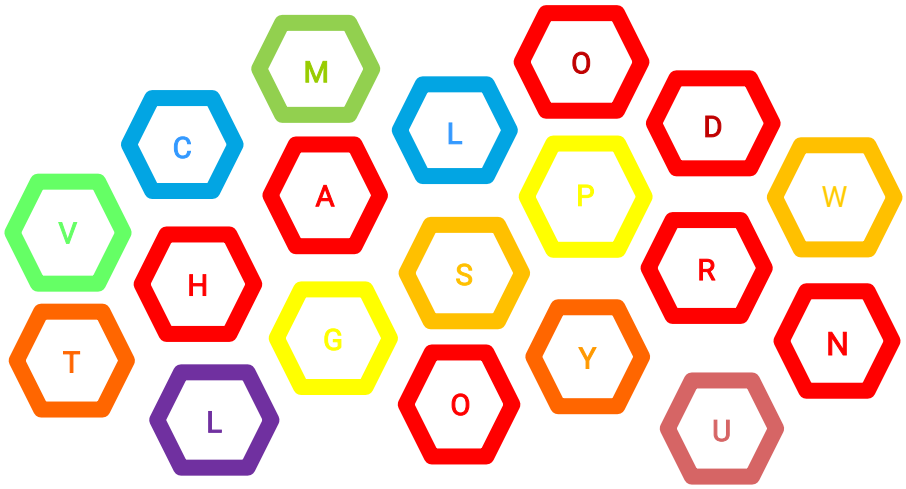

Complete the word, select the letter similar to the color of the box.

D_ _ EC_ _ E D _ _ _

2

Look at the shape. How many vertices are there?

count the arrow to solve the vertices, and encircle

the correct answer.

a) 7

b) 8

c) 6

d) 5

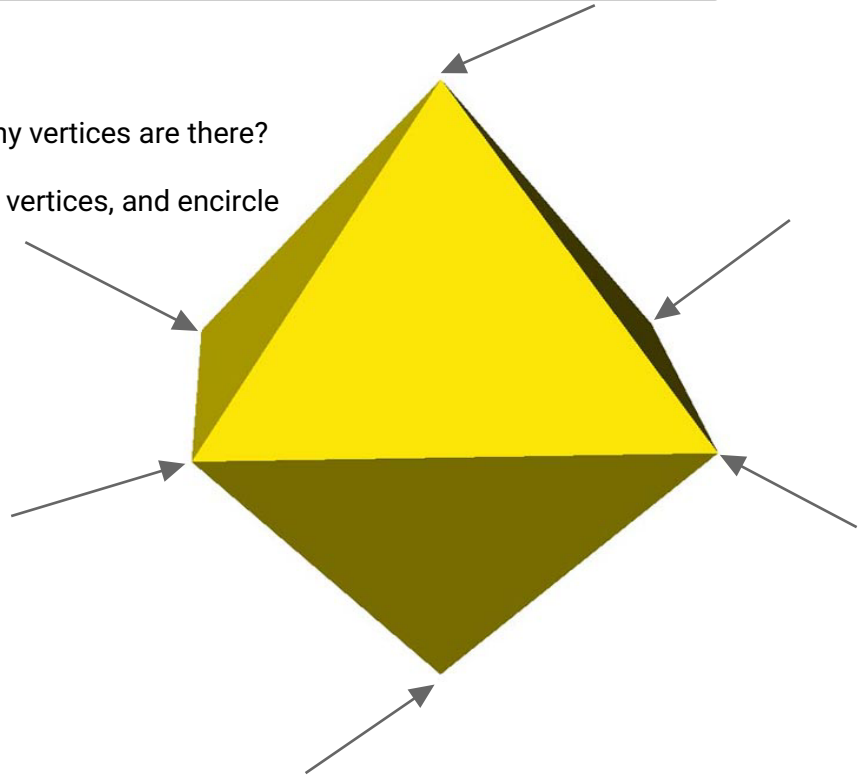

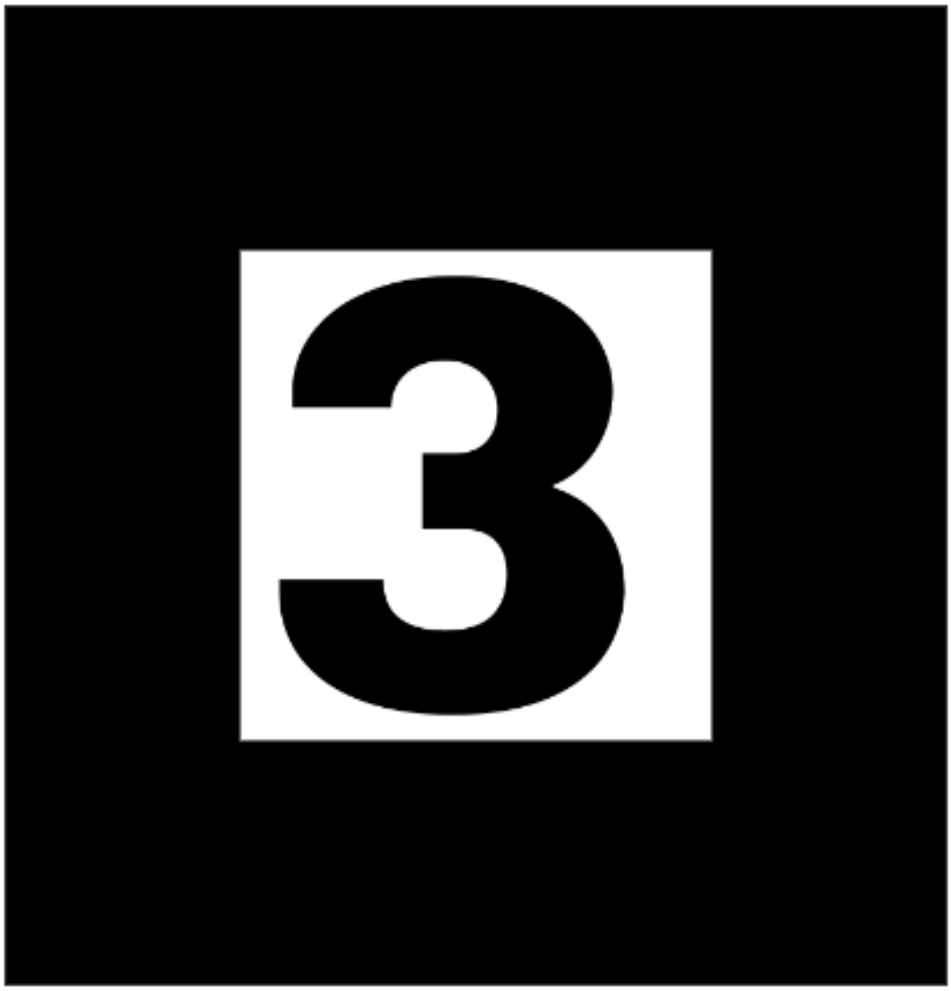

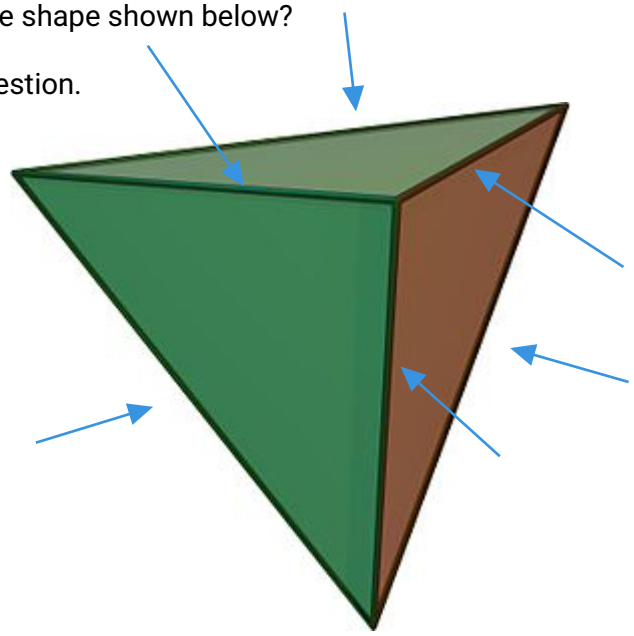

How many edges are there in the shape shown below?

Count the arrow to solve the question.

a) 2

b) 6

c) 4

d) 9

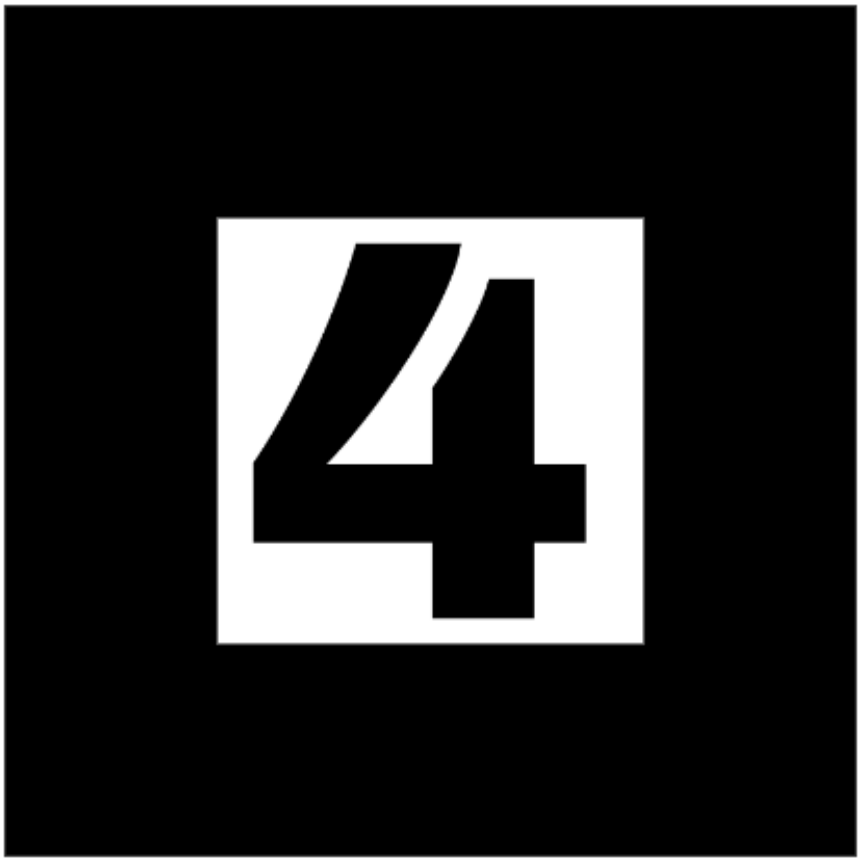

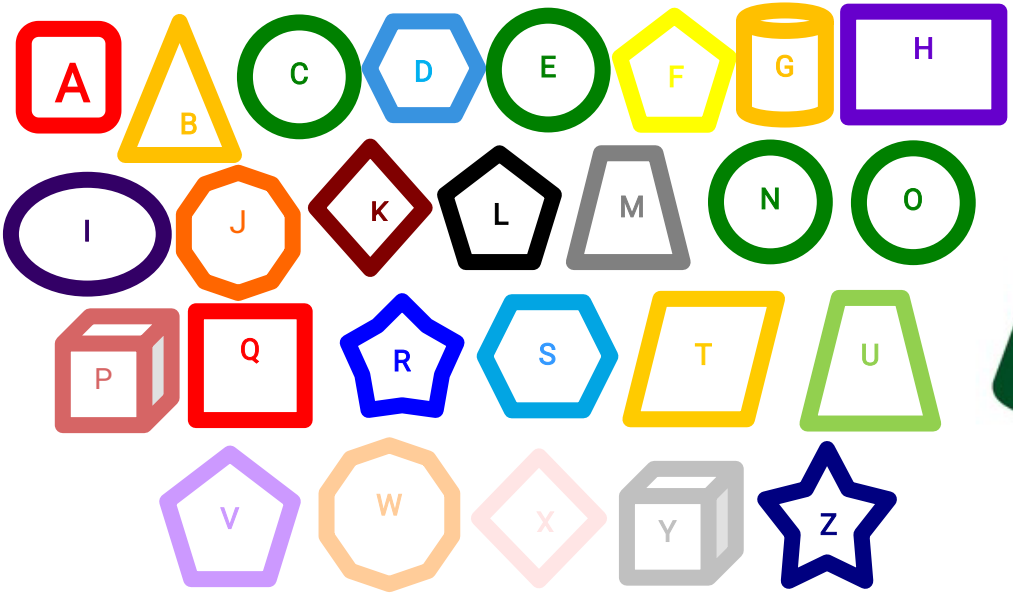

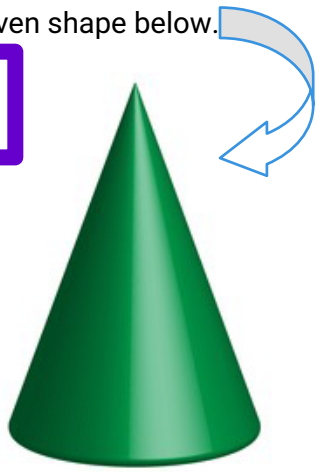

Recite the alphabet below and choose the same color as the one in the circle

list the words that you made and choose and think what is the name of the given shape below.

5

Connect the word to a corresponding image.

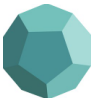

•Dodecahedron

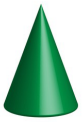

•Torus

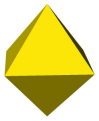

•Octahedron

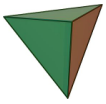

•Cone

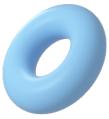

•Tetrahedron