INTELLEKTUAL QOBILIYAT DARAJASI (IQ)

1.

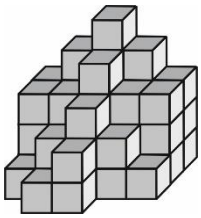

Ushbu shakl nechta yaxlit kublardan tashkil topgan?

A) 41 B) 47 C) 49 D) 52

2.

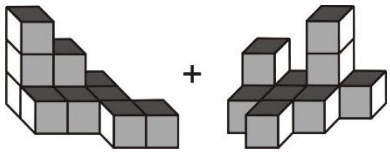

A)

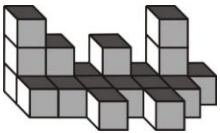

B)

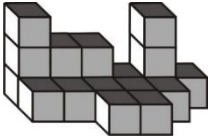

C)

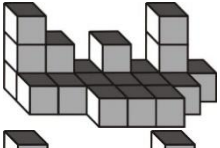

D)

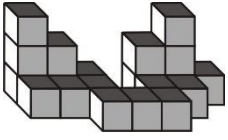

3. Jism uchta qismdan iborat bo`lib, har bir qism olti dona kubchalardan tashkil topgan va o`z rangiga ega. Rasmga qarab oq rangli qism qanday ko`rinishda ekanligini aniqlang.

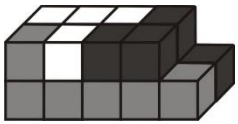

A)

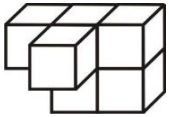

B)

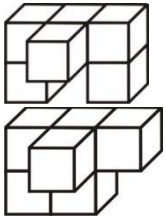

C)

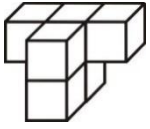

D)

4. Quyida keltirilgan bir xil shakllardan qay biri yoyilmaga to`g`ri keladi?

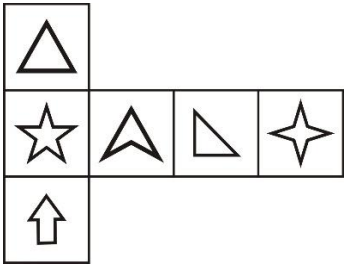

A)

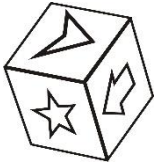

B)

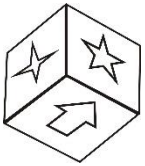

C)

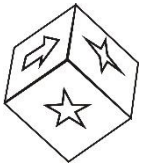

D)

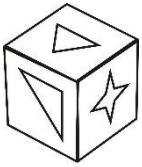

5.

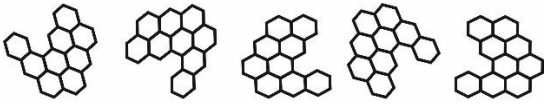

Quyidagilardan qay biri ortiqcha.

1 2 3 4 5

A) 4 B) 1 C) 3 D) 5

6.

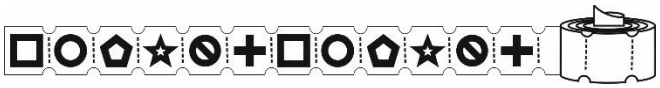

Oltita rasm stikerlar markasida quyida ko`rsatilgandek takrorlanadi. Ushbu g`altakning 132-stikeriga qanday rasm to`g`ri keladi?

A) 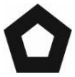 B) 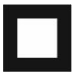

C) 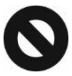 D) 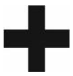

7.

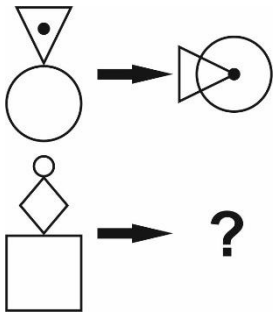

A) 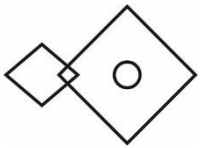

B) 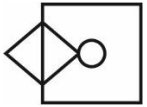

C) 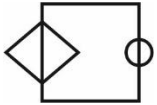

D) 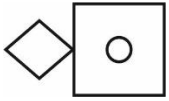

8.

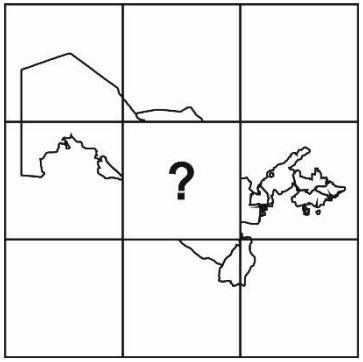

Mos qismni toping.

A) 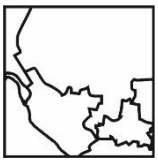

B) 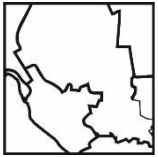

C) 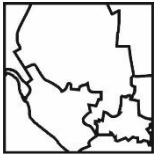

D) 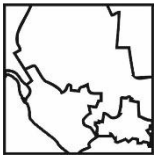

9.

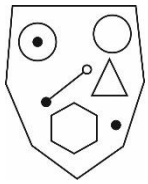

Keltirilgan javoblardan qaysi biri quyidagi shartga to`g`ri keladi?

A) 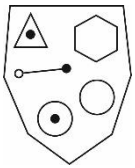

B) 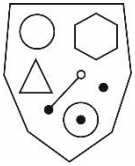

C) 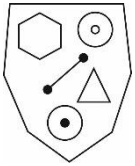

D) 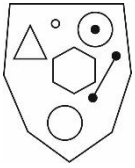

10. Sonlar qatorini davom ettiring
11, 6, 17, 23, 40, 63, .?.

A) 74 B) 72 C) 90 D) 103

11. Tushirib qoldirilgan raqamni toping.

8	9	11	14
11		14	17
13			19
14	15	17	

A) 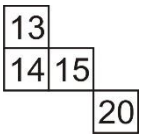

B) 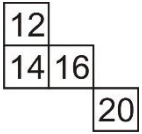

C) 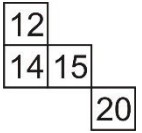

D) 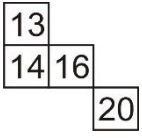

12. Quyida keltirilgan qonuniyat asosida raqamni toping.

17 (112) 39;
10 (60) 20;
28 (...) 49

A) 686 B) 330 C) 154 D) 576

13.

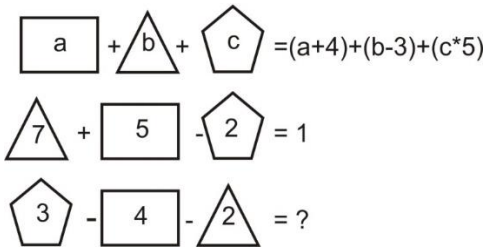

Quyida keltirilgan qonuniyat asosida raqamni toping.

A) -3 B) 2 C) 3 D) 5

14.

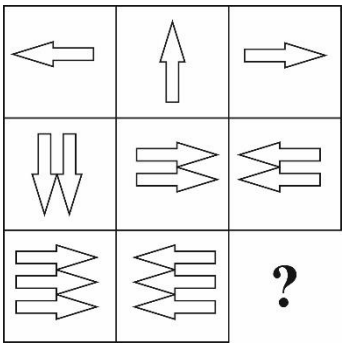

A) 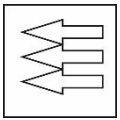

B) 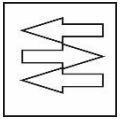

C) 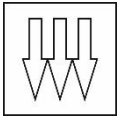

D) 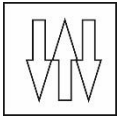

15. Birinchi so'zni to'ldiruvchi va oxirgi so'zni boshlovchi qavs ichidagi so’zni toping. Ushbu so'zda qaysi harf bor? **AYB(…)BOZ.**

A) K B) X C) R D) A

16. Agar **DILNORA** 7328164 ga teng bo’lsa, **NODIRA** nechiga teng?

A) 328164 B) 817364
C) 732816 D) 8328164

17. Quyidagi anagrammada keltirilgan shahar qaysi viloyatda joylashganligini toping. **SHAQIR**.

A) Xorazm B) Samarqand
C) Surxondaryo D) Qashqadaryo

18. **“ETIL”** so’zi **“SPIRT”** so’ziga ishora qilsa, **“CHAROS”** so’zi qaysi so’zga ishora qiladi?

A) Sharob B) Rang
C) Uzum D) Qiz

19. “YAKKASAROY” so’ziga bog’liq bo’lmagan so’zni toping.

A) Kasr B) Kasal
C) Soy D) Kosa

20. Quyidagilardan bir xil asosda birlashmagan so‘zni toping.

A) Kumush B) Oltin
C) Mis D) Zumrad