SPOOKY MATHS

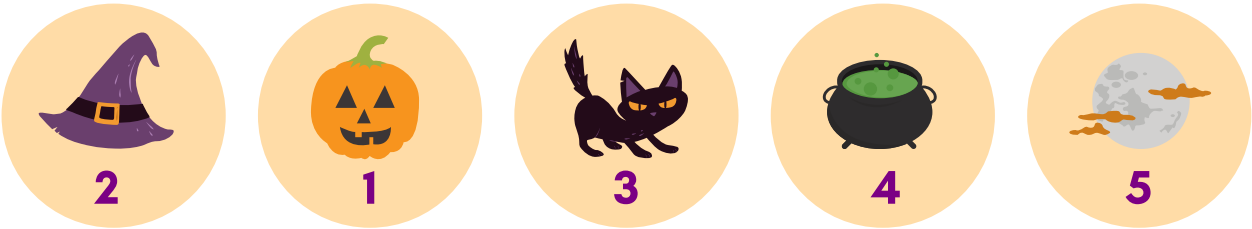

Instructions: Look at the key, then resolve the spooky maths problems!

1. 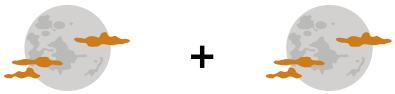 + = ☐

2. 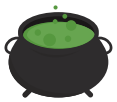 + 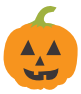 = ☐

3. 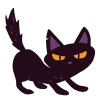 + 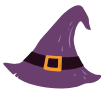 = ☐

4. 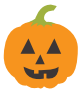 + 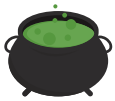 = ☐

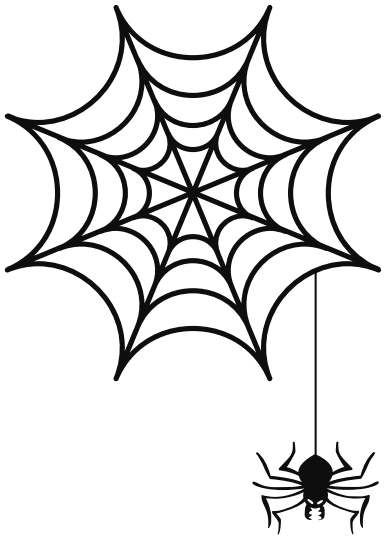

5. 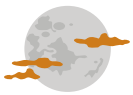 - 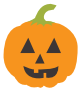 - 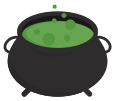 = ☐

6. 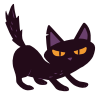 - 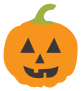 + 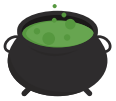 = ☐

7. 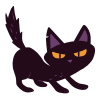 + 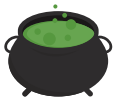 - 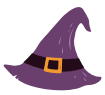 + 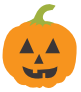 = ☐

8. 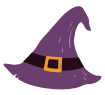 + 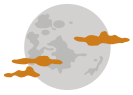 + 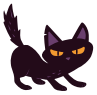 - 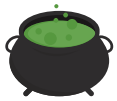 = ☐