Target: To read time to o'clock and half past on an analogue clock.

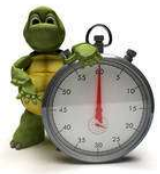

Can you help Tommy Tortoise by reading the times below the clocks and drawing the clock hands in the right place? For the last 3 clocks write the time in words in the boxes.

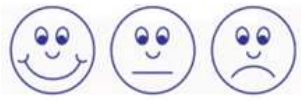

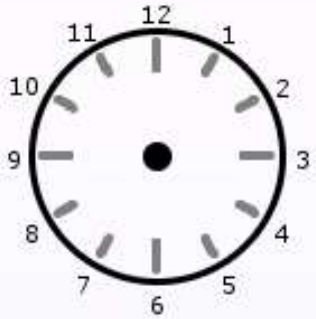

1 o'clock

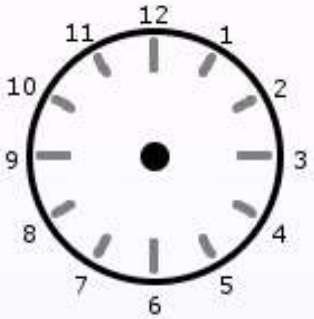

3 o'clock

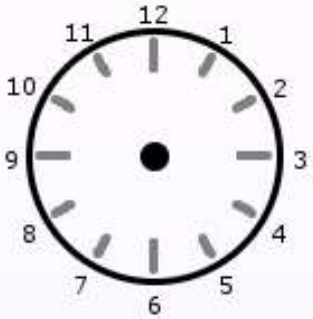

10 o'clock

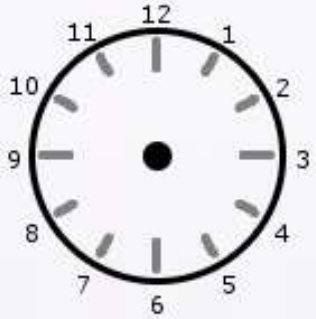

12 o'clock

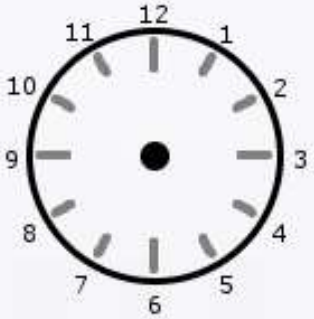

8 o'clock

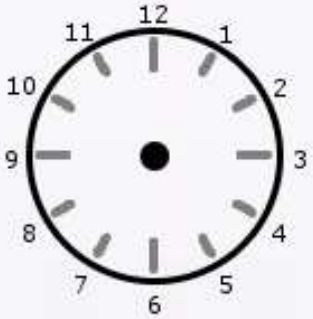

7 o'clock

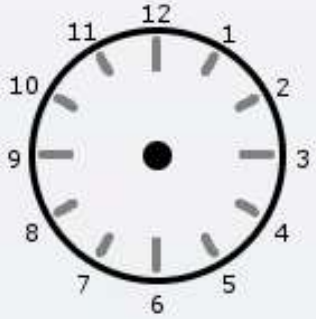

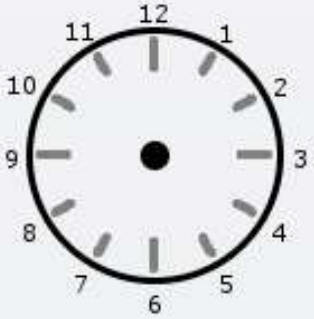

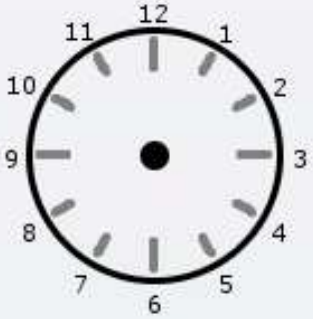

Target: To read time to o'clock and half past on an analogue clock.

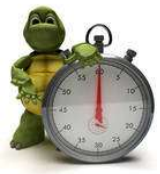

Can you help Tommy Tortoise by reading the times below the clocks and drawing the clock hands in the right place? For the last 3 clocks write the time in words in the boxes._

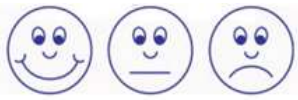

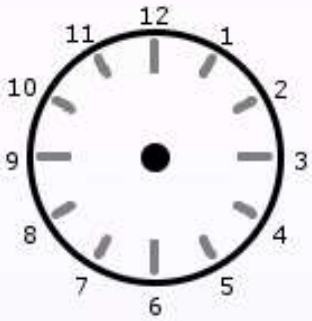

Draw 1:30

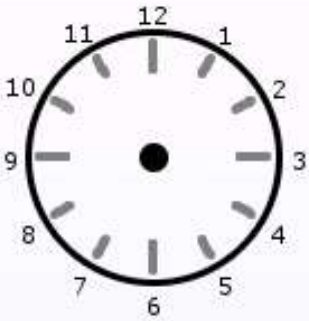

Draw 3:00

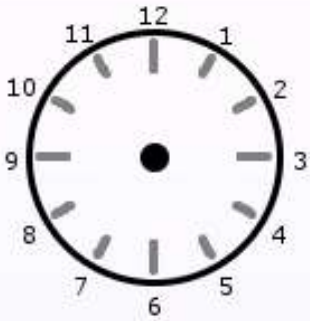

Draw 10:30

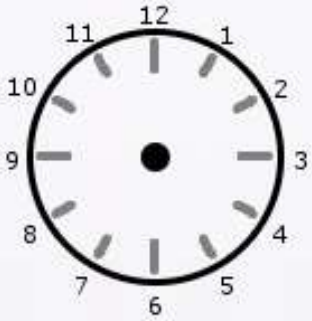

Draw 12:00

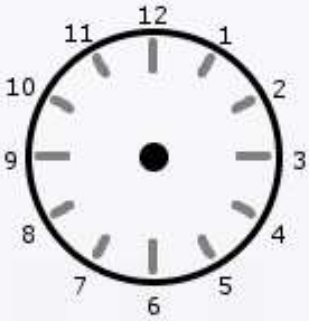

Draw 8:30

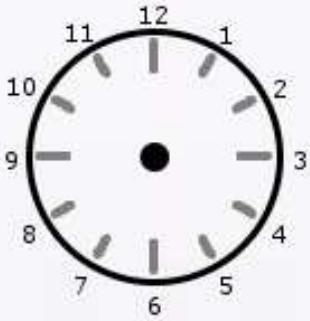

Draw 7:00

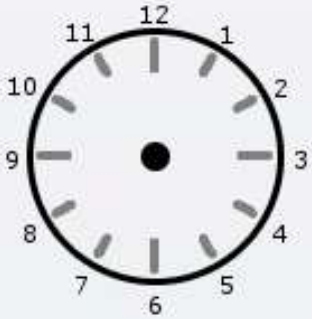

Draw 3:00

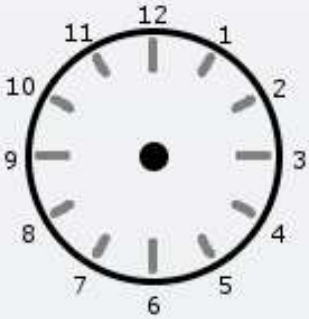

Draw 1:30

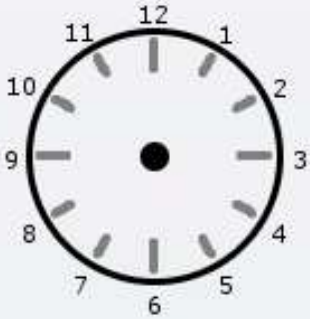

Draw 3:00

Target: To read time to o'clock and half past on an analogue clock.

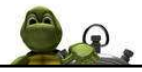

Half past 3

Half past 7

Half past 12