Ethan Dong
Due: 11/27/2023

Comp-Sci 303 Assignment 4

1.

Expression tree

(inorder: L, Ro, R): x / y + 3 * b / c (postorder: Ro, L, R)

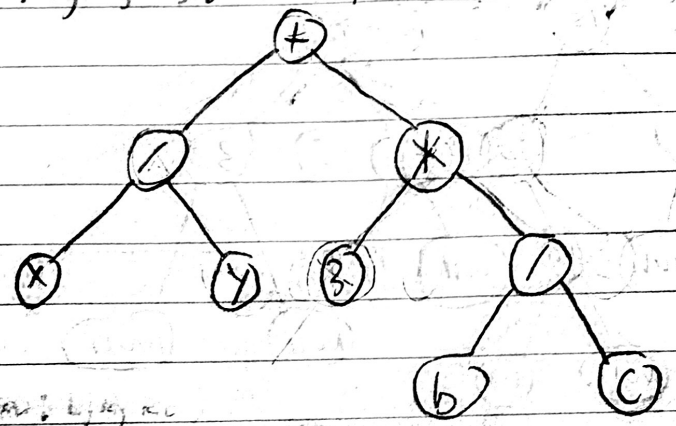

Postorder: (L, R, Ro): x y 2 + ab - c * / -

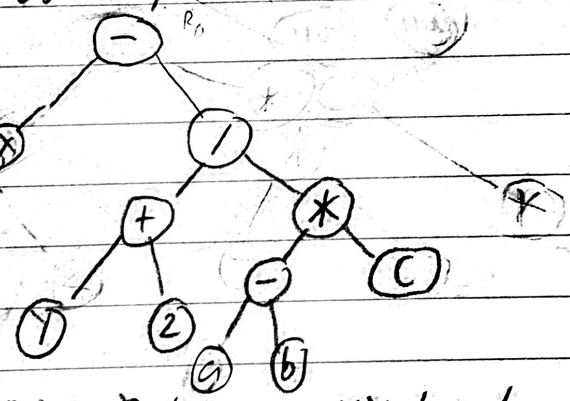

Preorder: (Ro, L, R): * + a - xy / cd

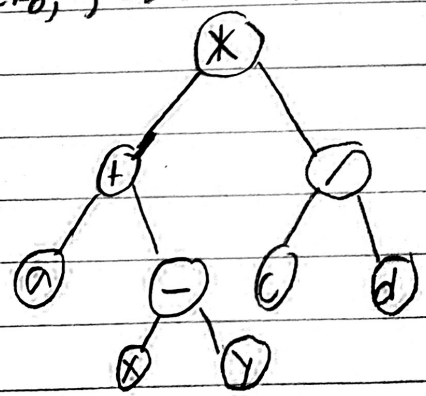

Created with Scanner Mini

Q2:

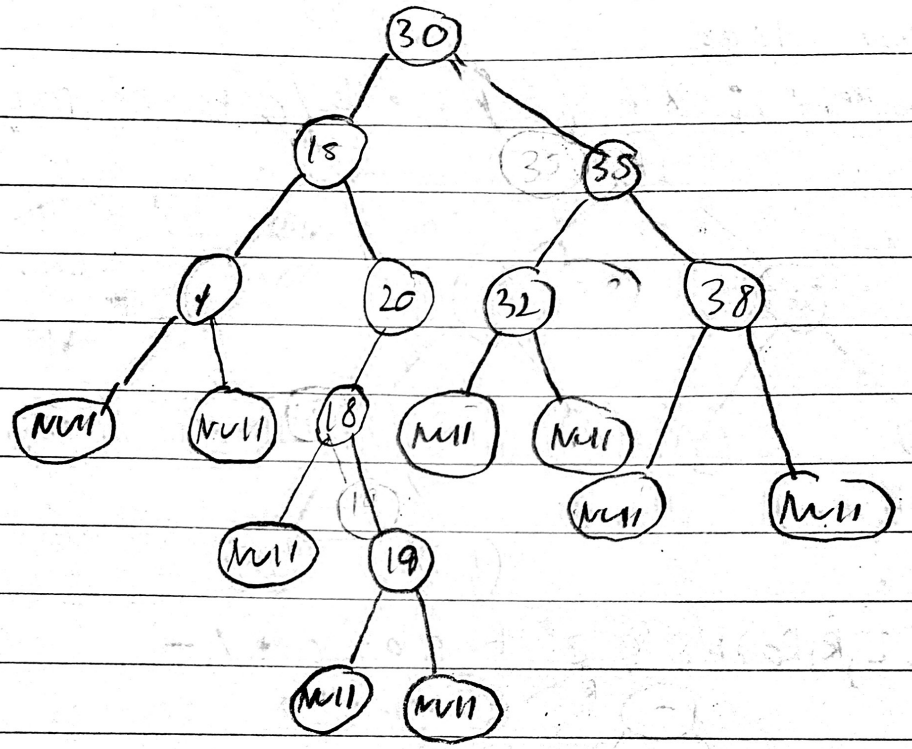

- Binary search tree:

Created with Scanner Mini