1. Burchaklar

1.

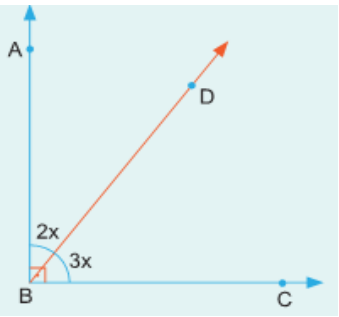

x ning qiymatini toping

A) 18
B) 10
C) 25
D) 16

2.

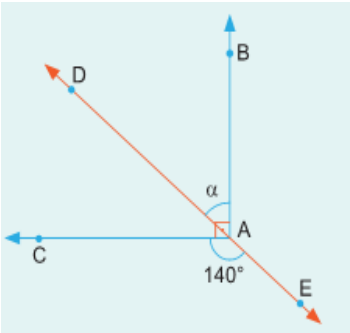

α ning qiymatini toping

A) 50
B) 40
C) 20
D) 70

3.

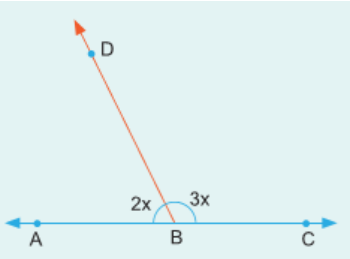

x ning qiymatini toping

A) 18
B) 20
C) 28
D) 36

4.

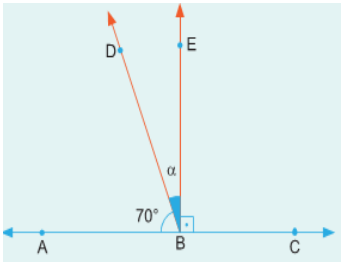

α ning qiymatini toping

A) 10
B) 20
C) 30
D) 15

5.

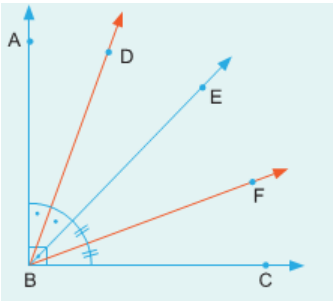

FBD burchakni aniqlang

A) 40
B) 50
C) 45
D) 55

XUDOYBERDIYEV SANJAR
+998914002800
Telegram: @Gra_ndtime

6.

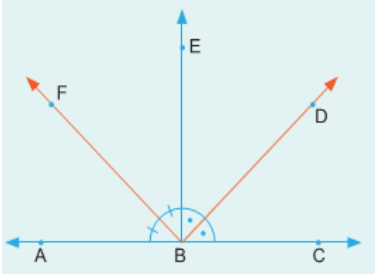

FBD burchakni aniqlang

A) 80
B) 90
C) 25
D) 65

7.

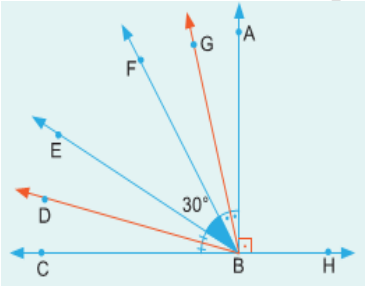

GBD burchakni aniqlang

A) 40
B) 50
C) 60
D) 80

8.

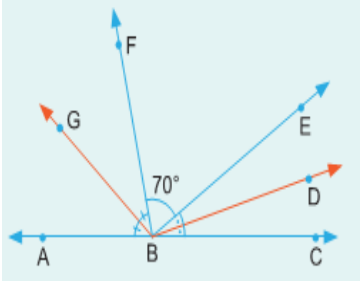

GBD burchakni aniqlang

A) 125
B) 120
C) 130
D) 110

9.

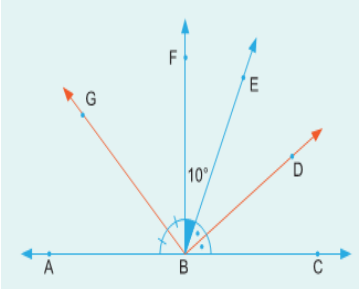

GBD burchakni aniqlang

A) 95
B) 85
C) 75
D) 65

10.

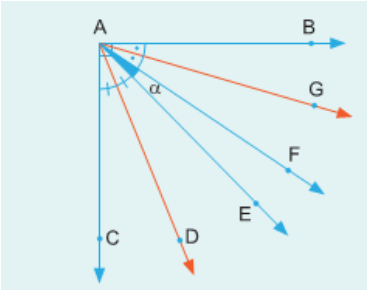

AB AC ga perpendikulyar. GAD=60^0 α ni toping

A) 20
B) 30
C) 10
D) 50

11. Qo`shni burchaklardan biri $100^0$ ga teng bo`lsa, ikkinchisini aniqlang

A) 80 B) 70 C) 60 D) 120

12.

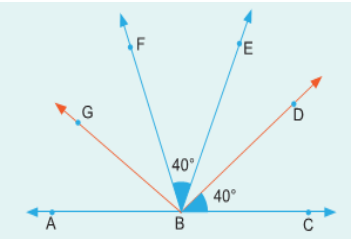

2ABG=2GBF=EBD bo`lsa, GBD burchakni toping

A) 115
B) 120
C) 125
D) 130

2. Parallel to`g`ri chiziqlar

13.

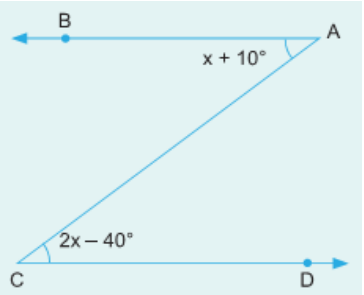

AB//CD bo`lsa, x-?

A) 32
B) 40
C) 20
D) 25

14.

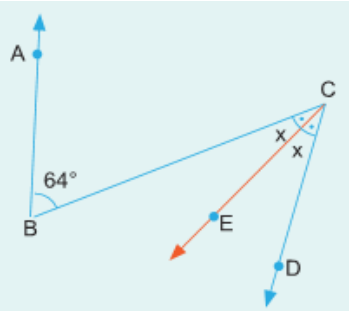

BA//CD bo`lsa, x-?

A) 28
B) 30
C) 32
D) 25

15.

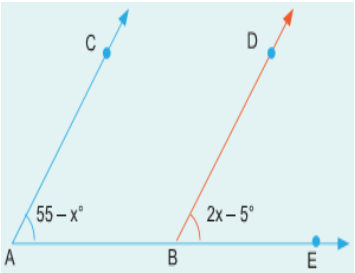

AC//BD bo`lsa, x-?

A) 10
B) 15
C) 20
D) 25

16.

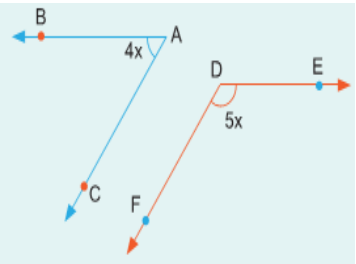

AB//DE;AC//DF, x-?

A) 20
B) 10
C) 25
D) 30

17.

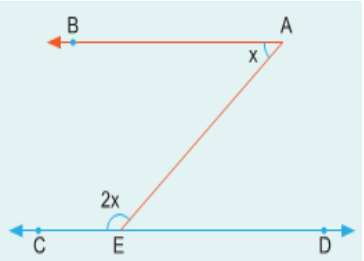

AB//CD bo`lsa, x-?

A) 50
B) 40
C) 30
D) 60

18.

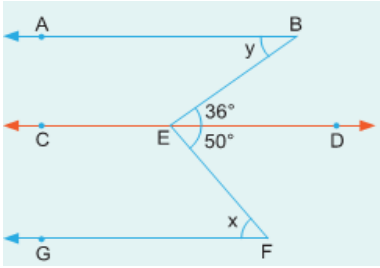

AB//CD//FG bo`lsa, x-y-?

A) 15
B) 13
C) 14
D) 16

19.

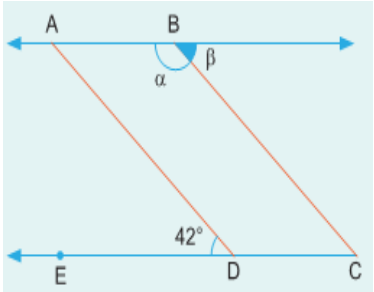

AB//CE; BC//AD bo`lsa, α-β-?

A) 100
B) 98
C) 96
D) 95

20.

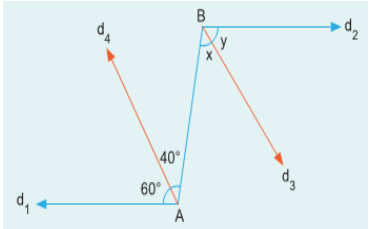

$d_1//d_2$; $d_3//d_4$. y/x ni toping

A) 1
B) 2
C) 1,5
D) 0,6

21.

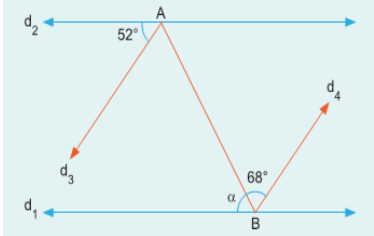

$d_1//d_2$; $d_3//d_4$. α-?

A) 60
B) 50
C) 40
D) 30

22.

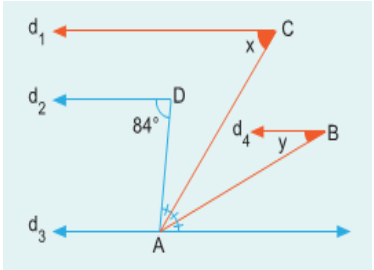

$d_1//d_2$; $d_3//d_4$. x-y ni toping

A) 15
B) 18
C) 20
D) 25

23.

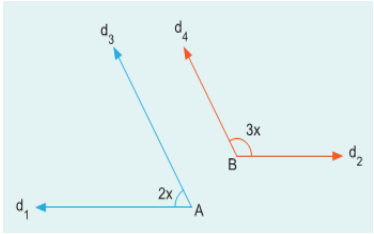

$d_1//d_2$; $d_3//d_4$. X-?

A) 36
B) 38
C) 25
D) 40

XUDOYBERDIYEV SANJAR
+998914002800
Telegram: @Gra_ndtime

24.

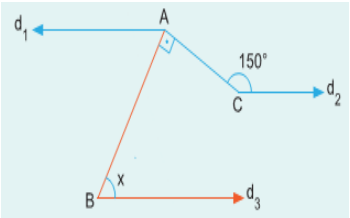

$d_1//d_2//d_3$. x-?

A) 60
B) 50
C) 40
D) 10

25.

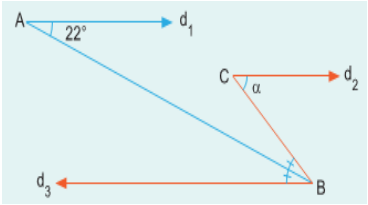

$d_1//d_2//d_3$. α-?

A) 45
B) 32
C) 44
D) 46

26.

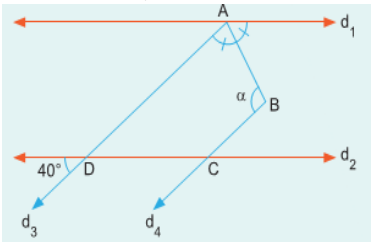

$d_1//d_2$; $d_3//d_4$. α-?

A) 100
B) 120
C) 110
D) 115

27.

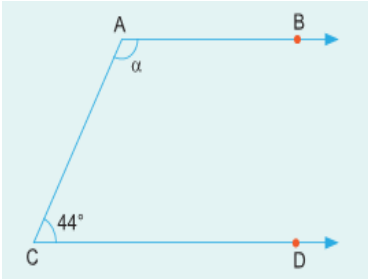

AB//CD. α-?

A) 130
B) 120
C) 136
D) 140

28.

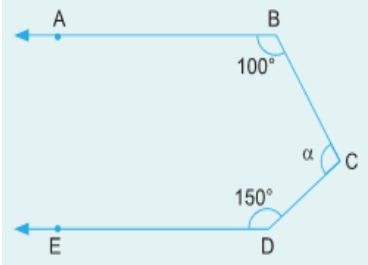

BA//DE. α-?

A) 100
B) 120
C) 110
D) 95

29.

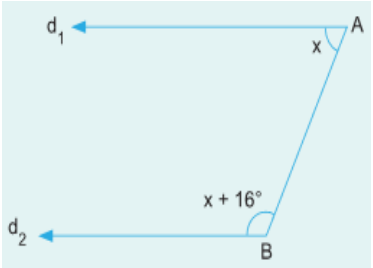

$d_1//d_2$. x-?

A) 80
B) 82
C) 81
D) 70

30.

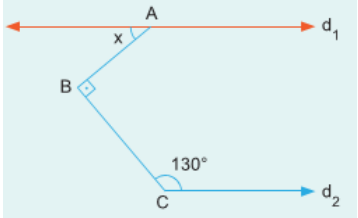

$d_1//d_2$. x-?

A)20
B) 30
C) 40
D) 50

31.

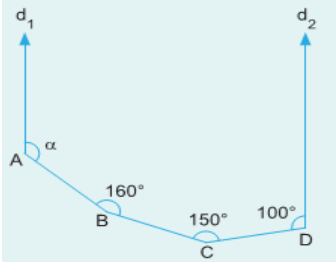

$d_1//d_2$. α-?

A) 120
B) 130
C) 150
D) 110

32.

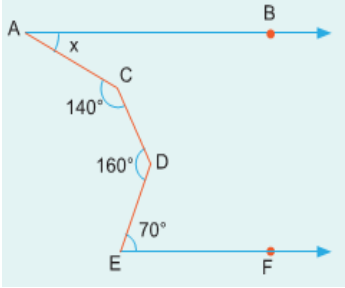

AB//EF. x-?

A) 50
B) 40
C) 10
D) 30

33.

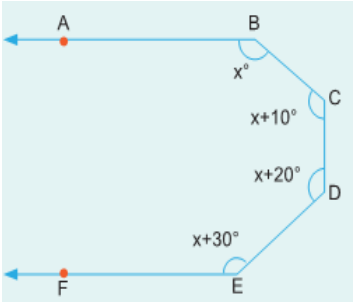

AB//FE. x-?

A) 120
B) 110
C) 130
D) 105

34.

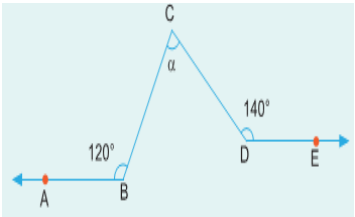

AB//DE. α-?

A) 80
B) 70
C) 50
D) 40

35.

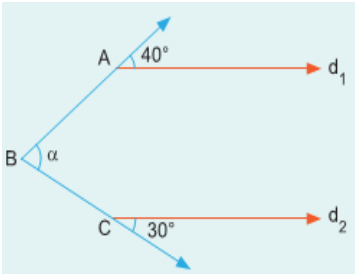

$d_1//d_2$. α-?

A) 70
B) 50
C) 60
D) 40

36.

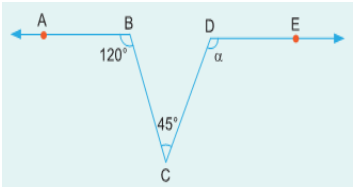

AB//DE. α-?

A) 15
B) 150
C) 105
D) 120

37.

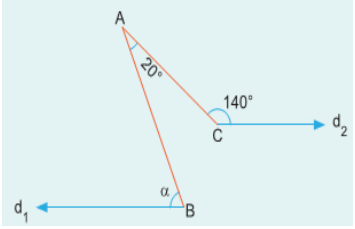

$d_1//d_2$. α-?

A) 50
B) 40
C) 60
D) 45

38.

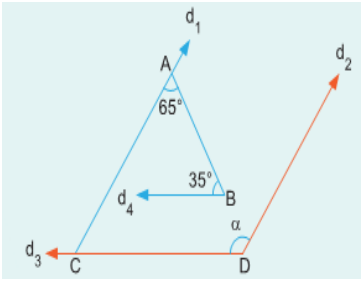

$d_1//d_2$; $d_3//d_4$. α-?

A) 80
B) 70
C) 90
D) 100

39.

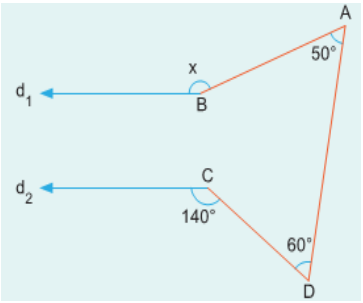

$d_1//d_2$. x-?

A) 150
B) 140
C) 120
D) 130

40.

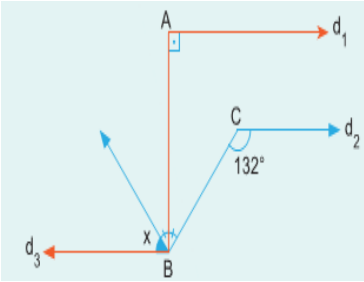

$d_1//d_2//d_3$. x-?

A) 36
B) 50
C) 48
D) 45

41.

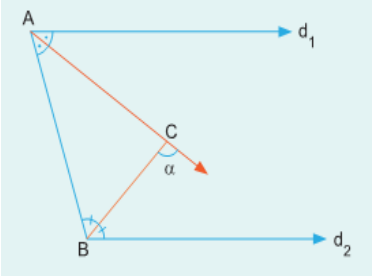

$d_1//d_2$. α-?

A) 90
B) 80
C) 70
D) 50

42.

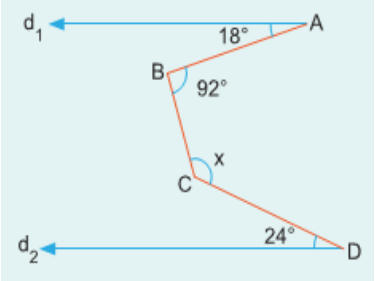

$d_1//d_2$. x-?

A) 120
B) 110
C) 130
D) 115

43.

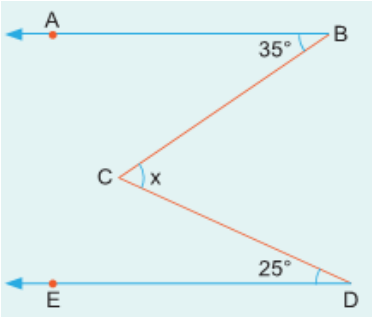

BA//DE. x-?

A) 30
B) 50
C) 40
D) 60

44.

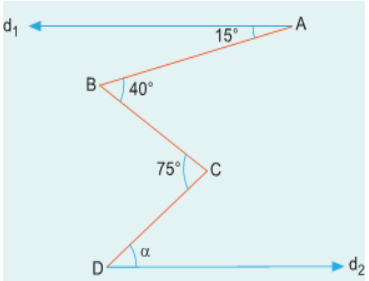

$d_1//d_2$. α-?

A) 50
B) 60
C) 40
D) 15

45.

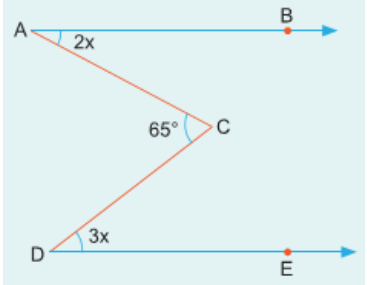

AB//DE. x-?

A) 12
B) 15
C) 14
D) 13

46.

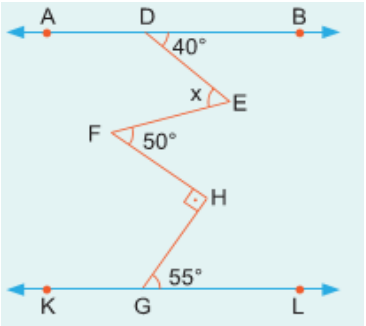

AB//KL. x-?

A) 45
B) 50
C) 60
D) 55

47.

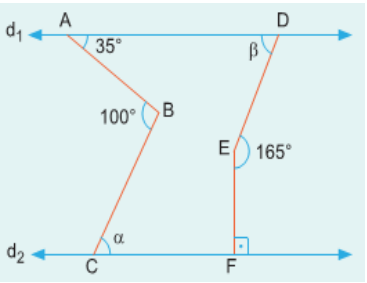

$d_1//d_2$. β-α-?

A) 10
B) 15
C) 20
D) 25

48.

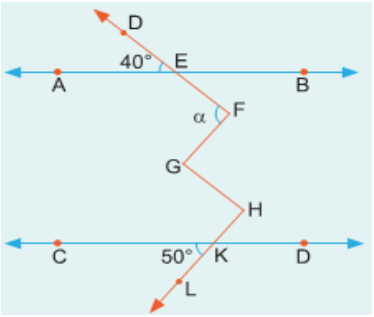

AB//CD; FG//HL. α-?

A) 80
B) 85
C) 90
D) 95

49.

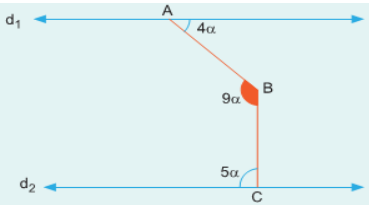

$d_1//d_2$. α-?

A) 20
B) 12
C) 18
D) 21

XUDOYBERDIYEV SANJAR
+998914002800
Telegram: @Gra_ndtime

50.

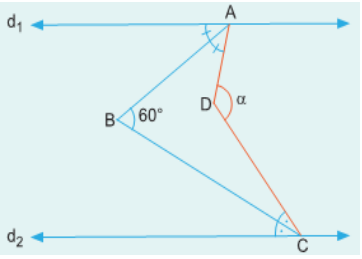

$d_1//d_2$. α-?

A) 120
B) 110
C) 140
D) 160

51.

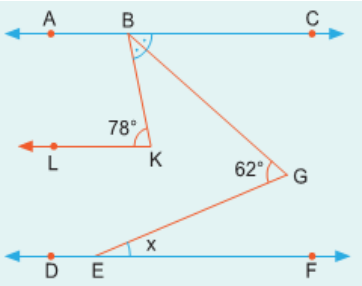

AC//KL//DF. x-?

A) 22
B) 20
C) 23
D) 25

52.

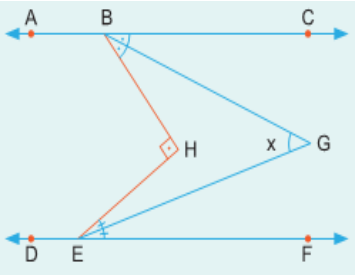

AC//DF. x-?

A) 40
B) 45
C) 30
D) 35

53.

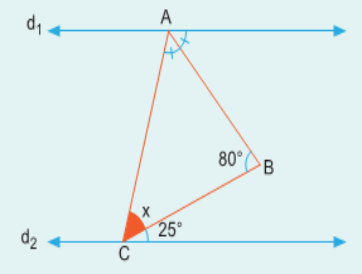

$d_1//d_2$. x-?

A) 45
B) 40
C) 30
D) 35

54.

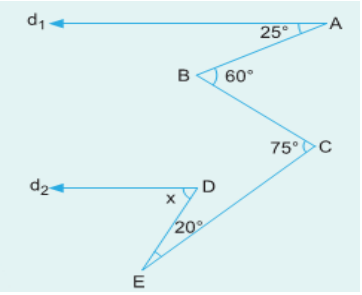

$d_1//d_2$. x-?

A) 60
B) 50
C) 40
D) 30

55.

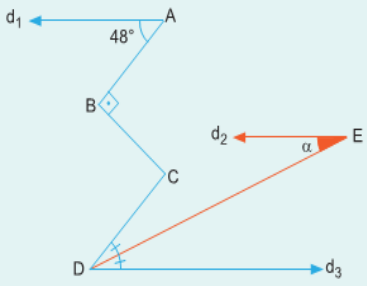

$d_1//d_2//d_3$ va AB//CD α-?

A) 22
B) 21
C) 23
D) 24

56.

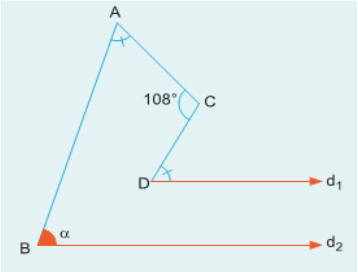

$d_1//d_2$. α-?

A) 70
B) 71
C) 72
D) 68

57.

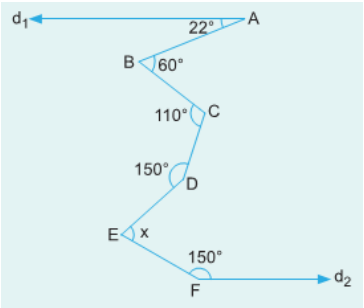

$d_1//d_2$. x-?

A) 70
B) 71
C) 72
D) 73

58.

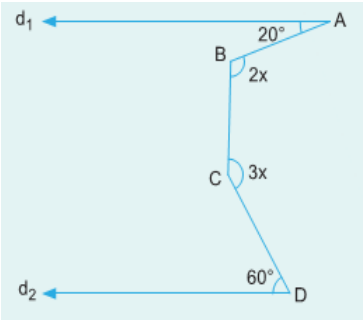

$d_1//d_2$. x-?

A) 50
B) 51
C) 52
D) 53

59.

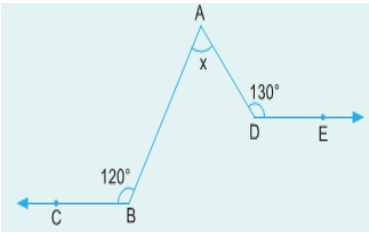

BC//DE. x-?

A) 50
B) 60
C) 70
D) 75
E) 80

60.

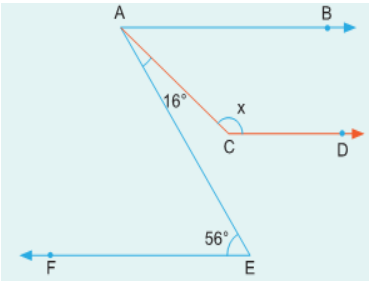

AB//CD//EF. x-?

A) 146
B) 140
C) 130
D) 126
E) 120

61.

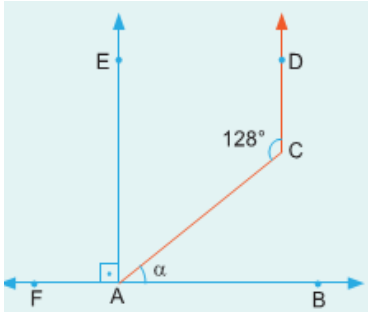

CD//AE; AE FB ga perpendikulyar. α-?

A) 28
B) 36
C) 38
D) 42
E) 48

62.

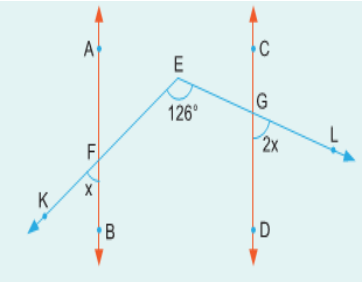

AB//CD. x-?

A) 42
B) 38
C) 36
D) 32
E) 28

63.

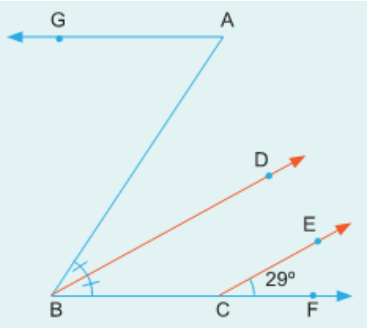

AG//BF; BD//CE. BAG-?

A) 29
B) 38
C) 48
D) 58
E) 69

64.

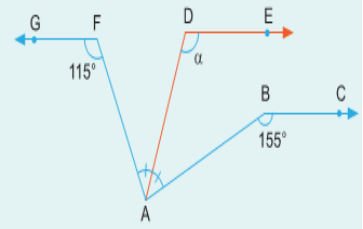

DE//FG//BC. α-?

A) 110
B) 105
C) 100
D) 90
E) 70

65.

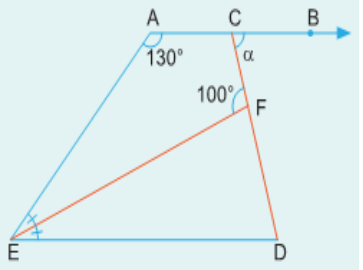

AB//ED. α-?

A) 55
B) 60
C) 65
D) 70
E) 75

66.

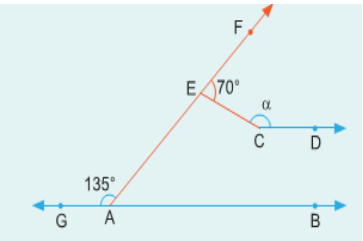

GB//CD. α-?

A) 150
B) 155
C) 160
D) 165
E) 170

67.

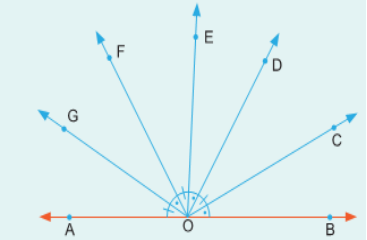

GOC burchakni toping

A) 60
B) 75
C) 90
D) 120
E) 150

XUDOYBERDIYEV SANJAR
+998914002800
Telegram: @Gra_ndtime

68.

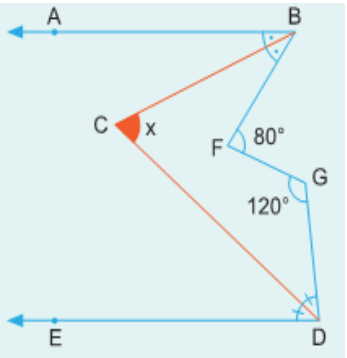

BA//DE. x-?

A) 70
B) 60
C) 55
D) 50
E) 40

3. Uchburchaklar

69. x-?

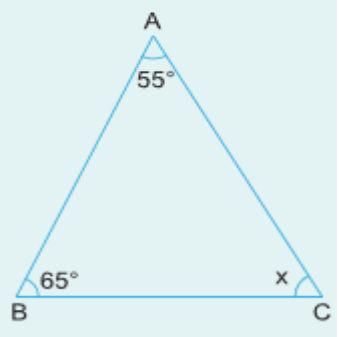

A) 60
B) 40
C) 50
D) 55

70. x-?

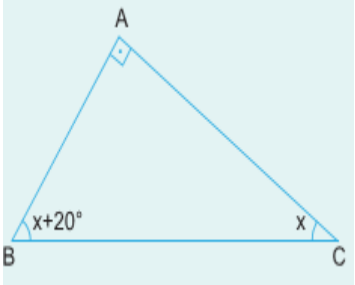

A) 30
B) 25
C) 35
D) 20

71. x-?

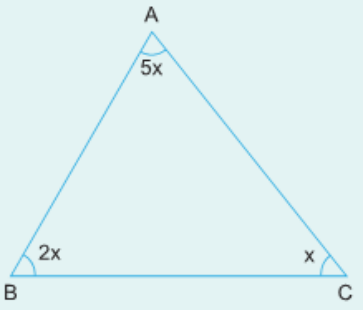

A) 22
B) 23
C) 22,5
D) 24

72. x-?

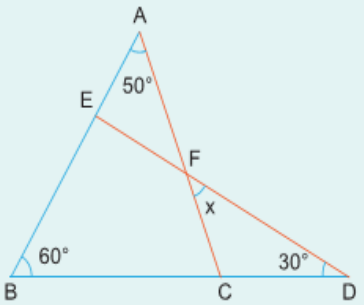

A) 30
B) 20
C) 40
D) 10

73. α-?

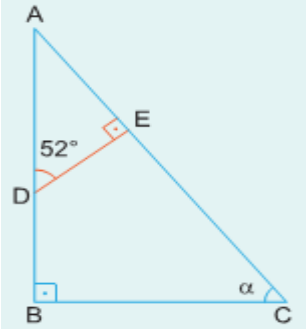

A) 41

B) 49

C) 50

D) 52

74. x-?

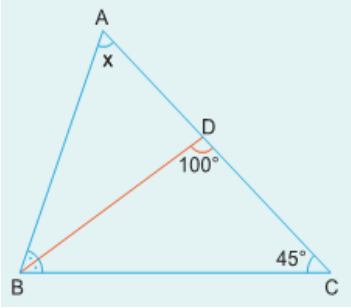

A) 55

B) 60

C) 65

D) 70

75. x-?

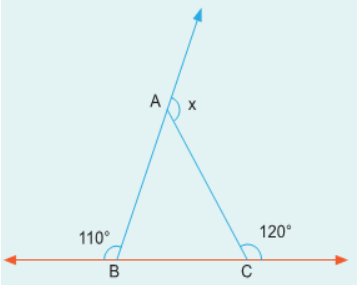

A) 130

B) 120

C) 110

D) 105

76. x-?

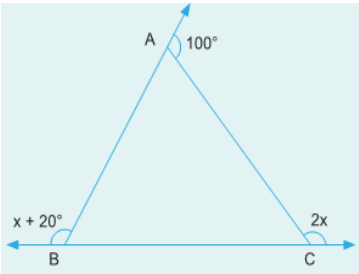

A) 80

B) 70

C) 50

D) 40

77. α-?

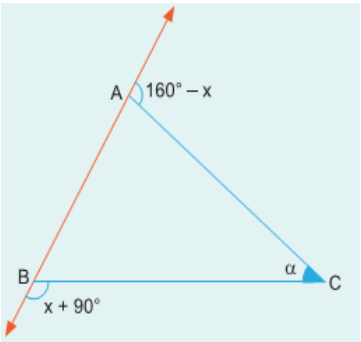

A) 70

B) 60

C) 50

D) 40

78. α-?

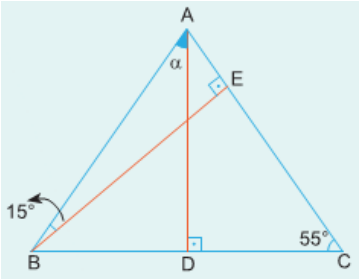

A) 30

B) 20

C) 40

D) 10

79. α-?

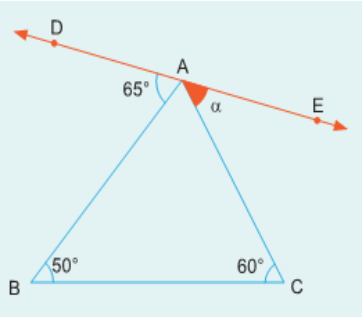

A) 45

B) 40

C) 35

D) 30

80. α-?

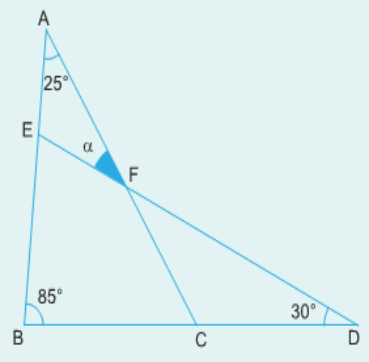

A) 50

B) 20

C) 40

D) 30

81. α-?

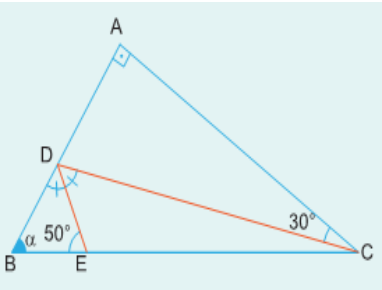

A) 80

B) 70

C) 50

D) 40

82.

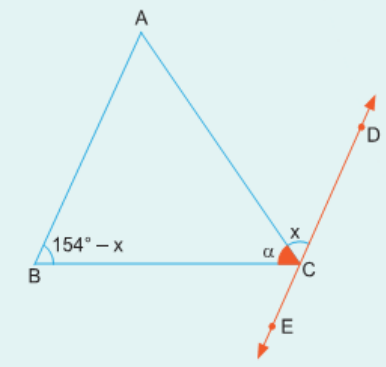

AB//DE. α-?

A) 13

B) 26

C) 50

D) 20

83. x-?

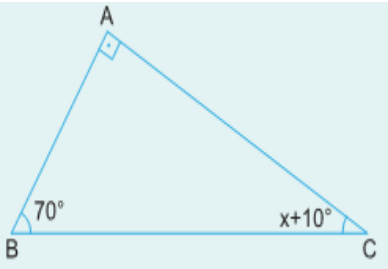

A) 5

B) 7

C) 10

D) 15

E) 20

XUDOYBERDIYEV SANJAR
+998914002800
Telegram: @Gra_ndtime

84. x-?

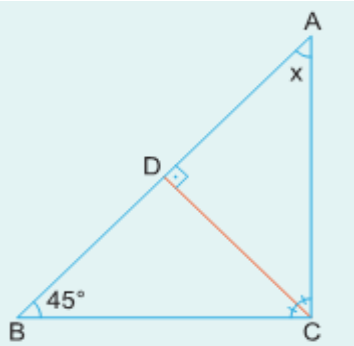

A) 80

B) 75

C) 60

D) 45

E) 35

85. x-?

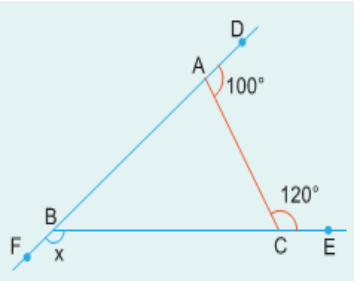

A) 150

B) 140

C) 130

D) 120

E) 100

86.x-?

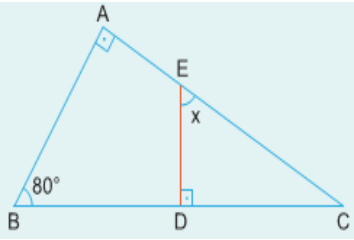

A) 80

B) 70

C) 60

D) 40

E) 10

87. x-?

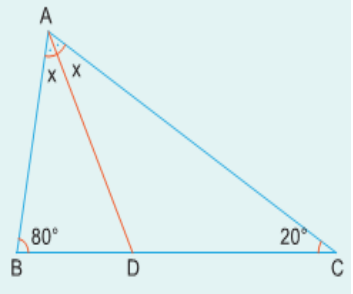

A) 40

B) 50

C) 60

D) 65

E) 70

88. x-?

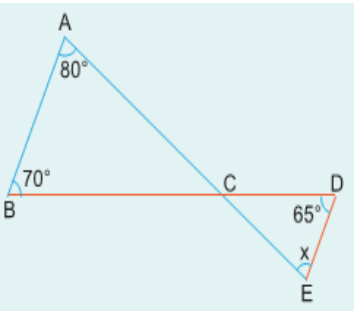

A) 45

B) 55

C) 65

D) 75

E) 85

89. x-?

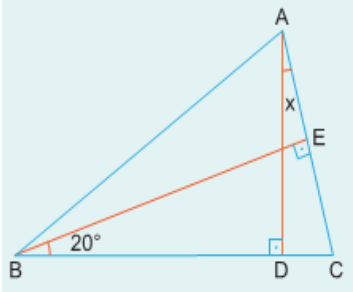

A) 10

B) 20

C) 30

D) 40

E) 70

90. x-?

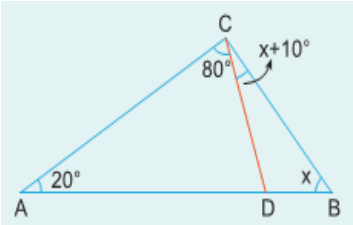

A) 15
B) 20
C)25
D)35
E)45

91. x-?

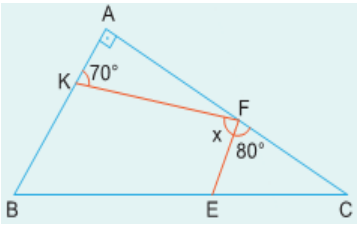

A) 20
B) 30
C) 40
D) 50
E) 80

92.

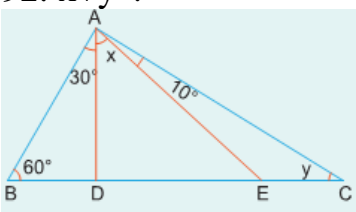

x+y-?

A) 60
B) 70
C) 80
D) 90
E) 100

93. x-?

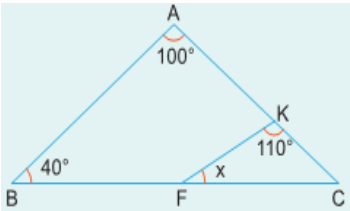

A) 30
B) 35
C) 40
D) 45
E) 50

94. x-?

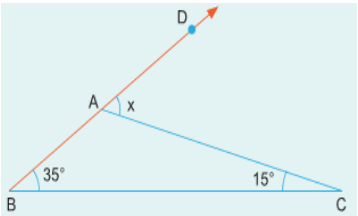

A) 50
B) 40
C) 30
D) 20

95.x-?

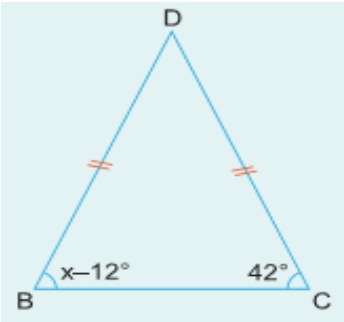

A) 54
B) 55
C) 32
D) 15

96. x-?

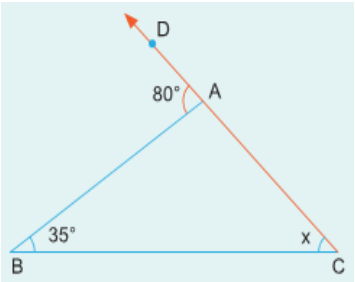

A) 45
B) 20
C) 50
D) 20

97. α-?

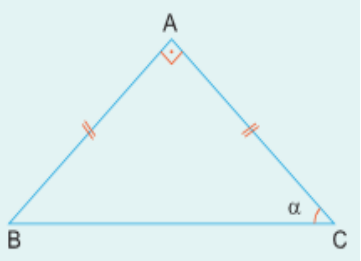

A) 50
B) 40
C) 45
D) 20

98. x-?

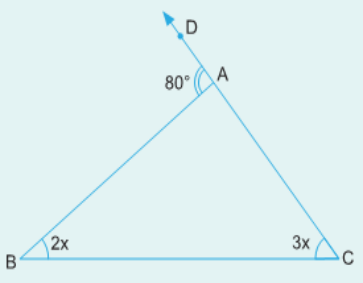

A) 16
B) 20
C) 40
D) 10

99. α-?

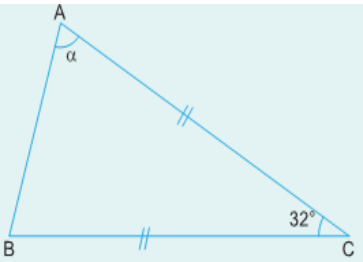

A) 76
B) 74
C) 54
D) 64

100. α-?

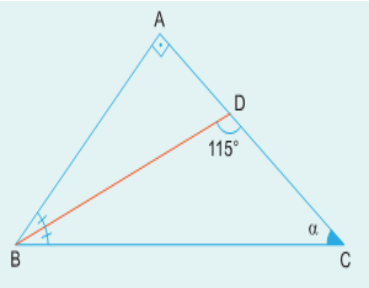

A) 20
B) 30
C) 40
D) 50

101. x-?

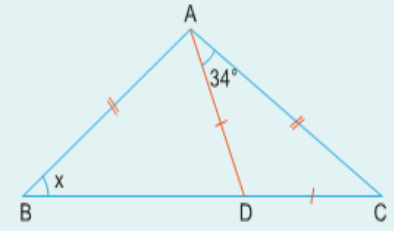

A) 24
B) 44
C) 34
D) 54

102. x-?

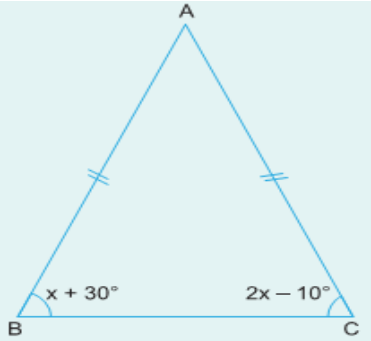

A) 80
B) 50
C) 35
D) 40

103. x-?

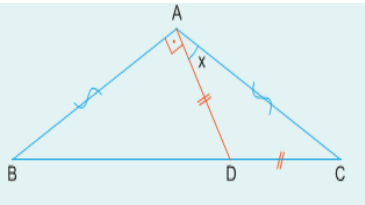

A) 20
B) 30
C) 15
D) 25

104.x-?

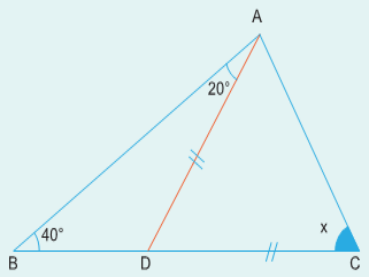

A) 50
B) 60
C) 70
D) 40

105. x-?

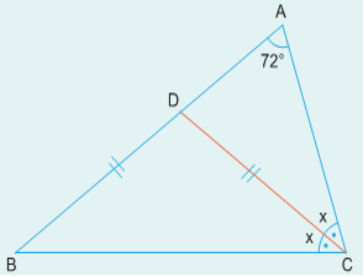

A) 36
B) 26
C) 16
D) 46

106. α-?

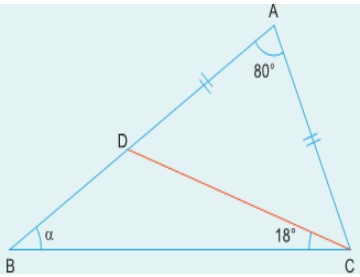

A) 22
B) 12
C) 32
D) 42

107.

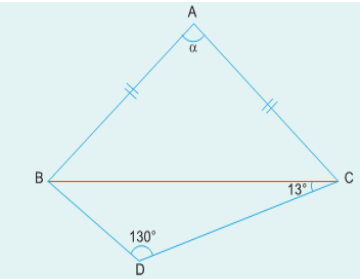

DB//AC α-?

A) 110
B) 105
C) 106
D) 104

108. α-?

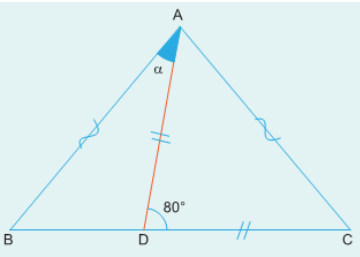

A) 20
B) 30
C) 15
D) 25

XUDOYBERDIYEV SANJAR
+998914002800
Telegram: @Gra_ndtime

109. α-?

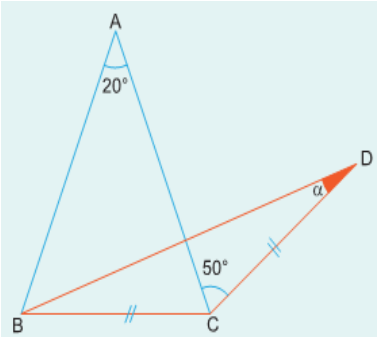

A) 5
B) 10
C) 15
D) 20
E) 25

110.

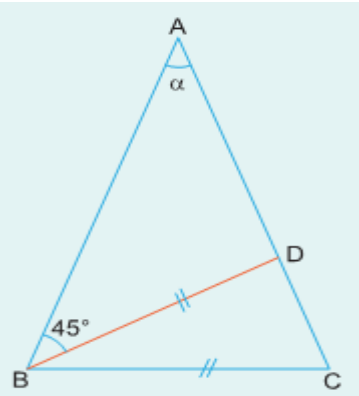

AB=AC. α-?

A) 30
B) 40
C) 45
D) 50
E) 60

111.

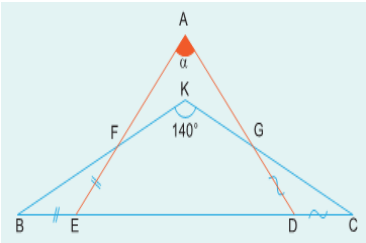

BE=EF; DC=DG. α-?

A) 130
B) 120
C) 100
D) 90
E) 80

112.

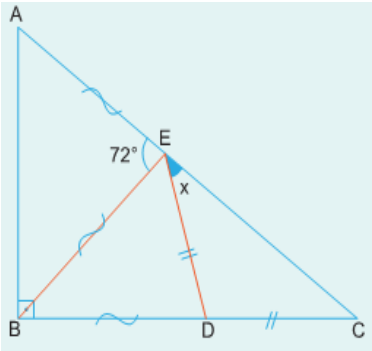

AE=BE=BD; DE=DC. x-?

A) 18
B) 24
C) 36
D) 42
E) 54

113. x-?

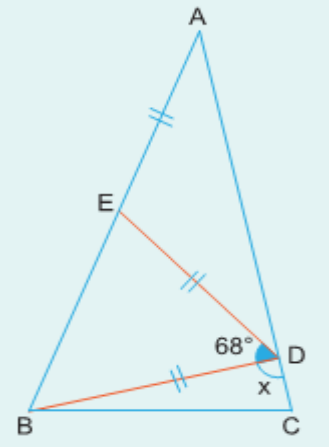

A) 84
B) 72
C) 70
D) 68
E) 58

114. x-?

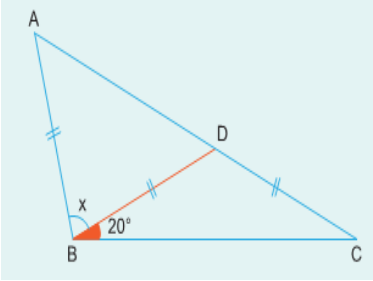

A) 95
B) 100
C) 115
D) 120
E) 125

115.

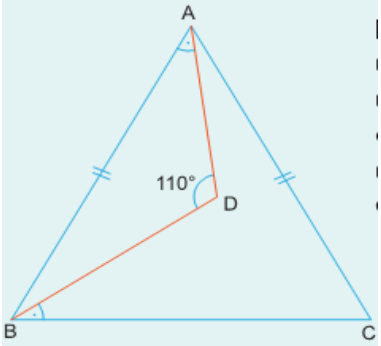

BAC burchakni toping

A) 70
B) 60
C) 50
D) 40
E) 30

116. α-?

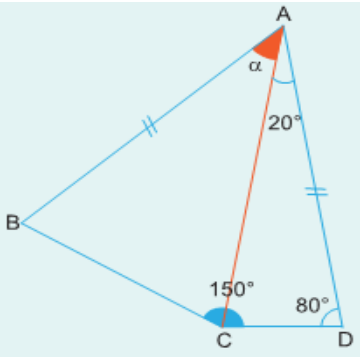

A) 30
B) 40
C) 50
D) 55
E) 60

117.

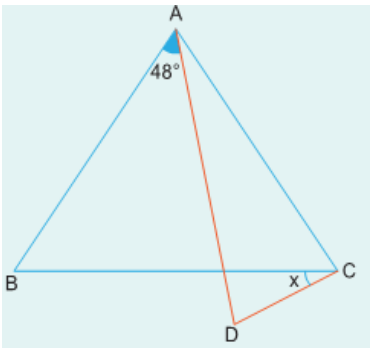

AB=AC=AD. x-?

A) 24
B) 20
C) 18
D) 14
E) 17

118. α-?

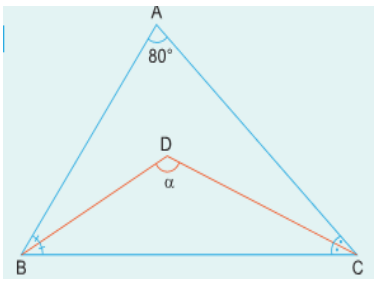

A) 120
B) 110
C) 130
D) 140

XUDOYBERDIYEV SANJAR
+998914002800
Telegram: @Gra_ndtime

119. α-?

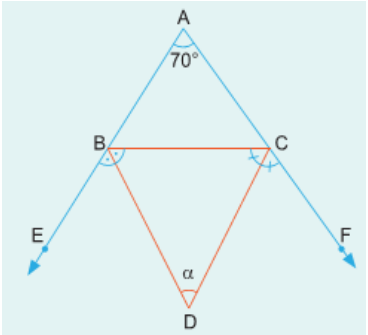

A) 40
B) 45
C) 50
D) 55

120. α-?

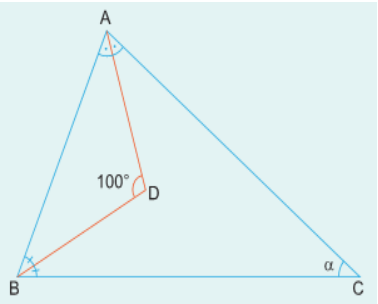

A) 10
B) 15
C) 20
D) 25

121. α-?

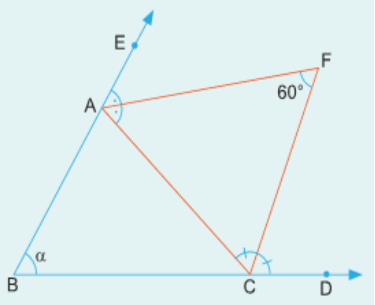

A) 50
B) 60
C) 55
D) 65

122. x-?

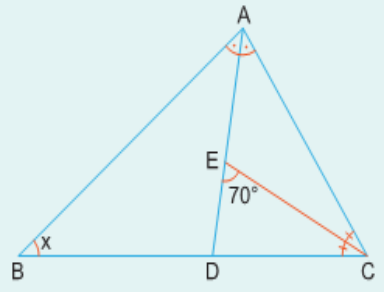

A) 30
B) 35
C) 40
D) 45

123. α-?

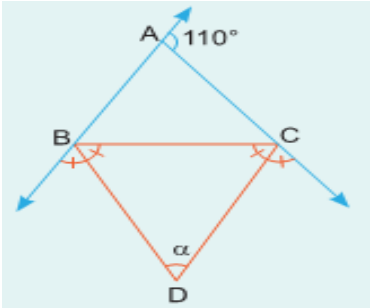

A) 50
B) 45
C) 55
D) 40

124. α-?

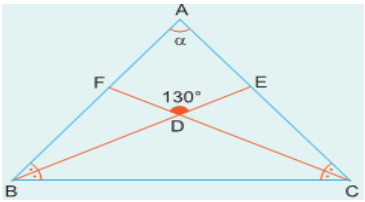

A) 90
B) 70
C) 80
D) 50

125.

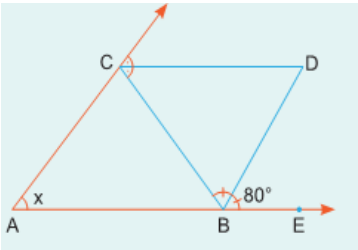

DC//AE. x-?

A) 10

B) 15

C) 20

D) 25

126. x-?

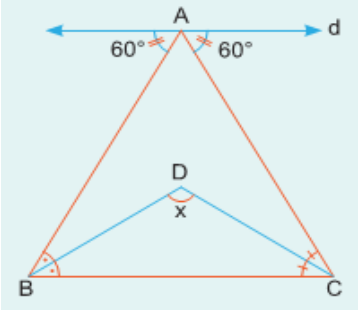

A) 110

B) 115

C) 120

D) 125

127.

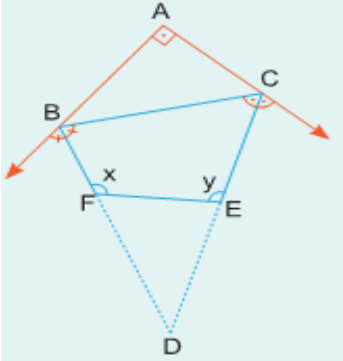

x+y-?

A) 125

B) 200

C) 225

D) 230

128. α-?

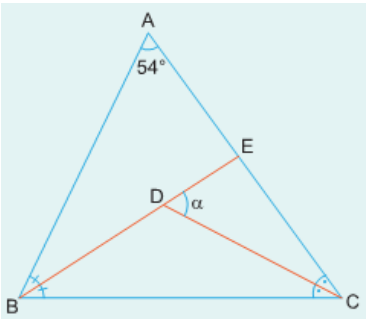

A) 53

B) 56

C) 63

D) 66

129. x-?

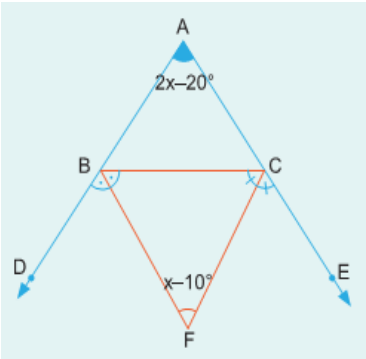

A) 45

B) 55

C) 65

D) 15

XUDOYBERDIYEV SANJAR
+998914002800
Telegram: @Gra_ndtime

130. α-?

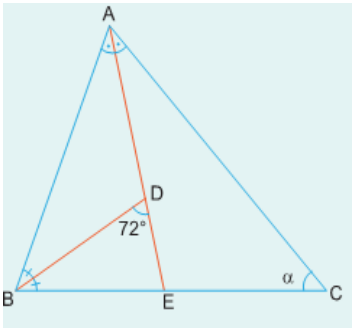

A) 26

B) 36

C) 46

D) 56

131. α-?

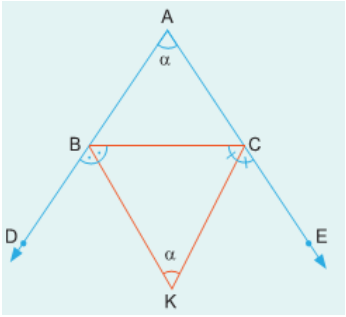

A) 60

B) 50

C) 40

D) 30

132. α-β-?

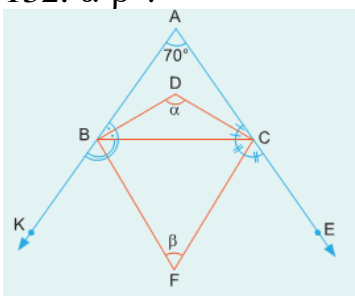

A) 60

B) 70

C) 50

D) 40

133. x-?

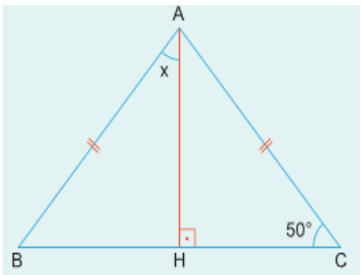

A) 40

B) 50

C) 60

D) 20

134. α-?

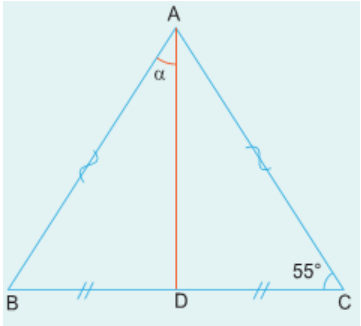

A) 30

B) 35

C) 40

D) 45

135. α-?

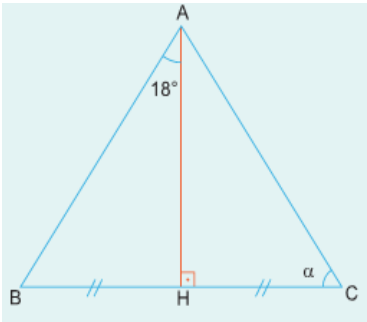

A) 72

B) 62

C) 52

D) 42

136. x-?

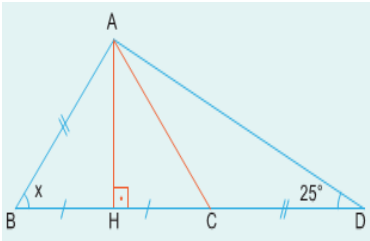

A) 80

B) 40

C) 50

D) 30

137. α-?

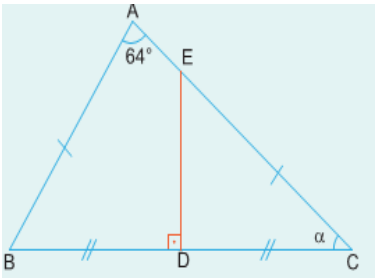

A) 22

B) 32

C) 42

D) 52

138. α-?

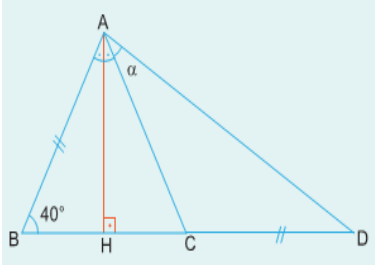

A) 10

B) 15

C) 20

D) 25

139. x-?

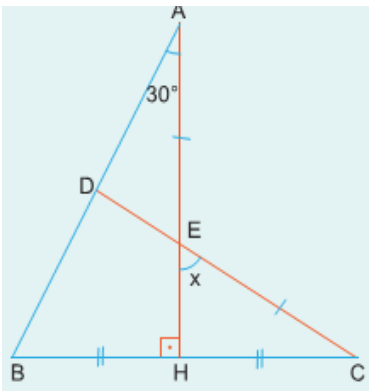

A) 60

B) 65

C) 55

D) 50

140. α-?

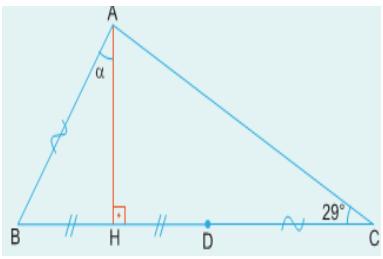

A) 12

B) 22

C) 32

D)25