Okunuşları verilmiş olan saatlere uygun akrep ve yelkovanı çizelim.

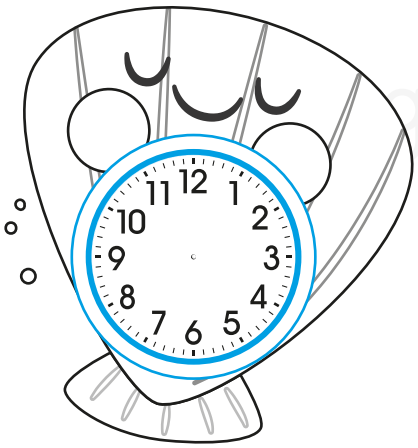

Saat altı

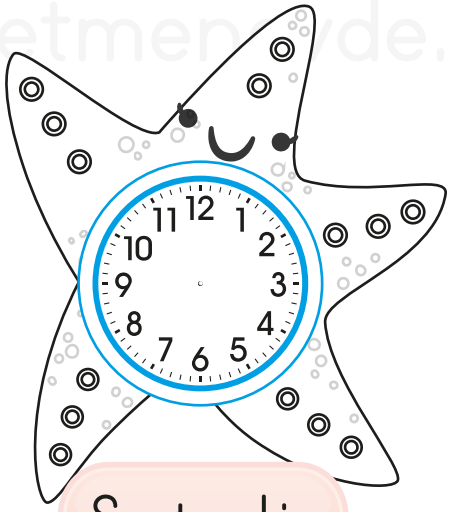

Saat sekiz

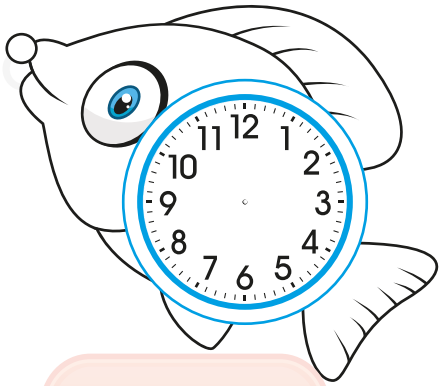

Saat on

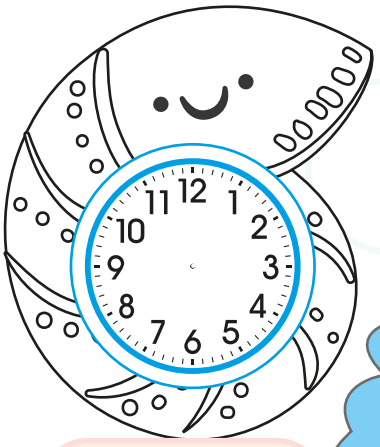

Saat üç

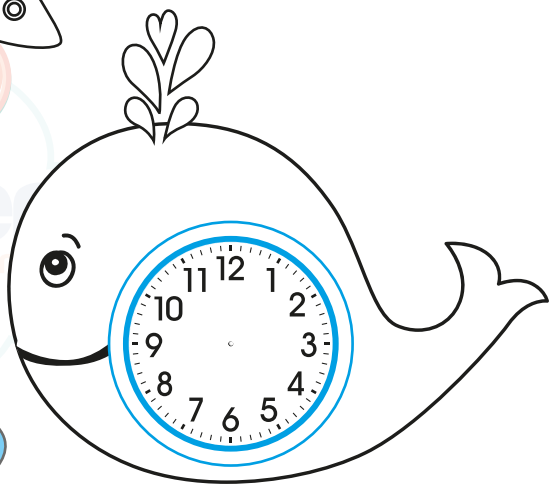

Saat dokuz

Unutma! Tam saatlerde yelkovan 12'yi gösterir.

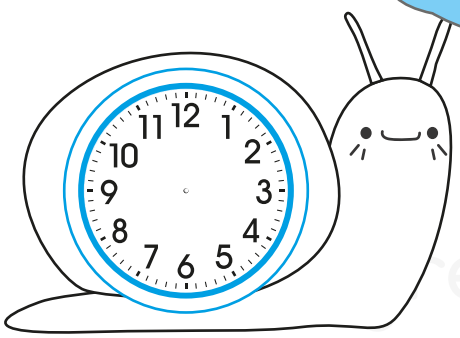

Saat yedi

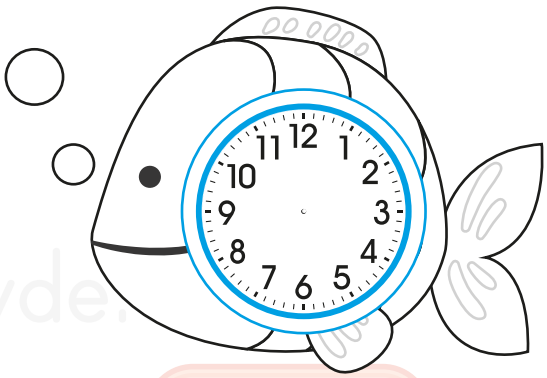

Saat beş