Mathematics Activities - Grade 3 Term 1 Opener Exam 2024 Set 1

Questions

1. **NUMBERS**

   WRITE IN WORDS OR SYMBOLS

   1. Eighty one = _____
   2. 47 = _____

2. **Fill in the missing numbers.**

   1. 60, 70, 80, 90, _____
   2. 23, 21, 19, 17, _____

3. What is a quarter of 12?

4. **ADD**

   1.
   $$\begin{array}{r} 8 \\ 5 \\ +\ 5 \\ \hline \\ \hline \end{array}$$
   2. 4 + 5 + 8 = _____
   3. 756 + 21 _____

5. Terry has 10 mangoes. She gave $^1/_2$ of the mangoes to Lilian. How many mangoes did she remain with?

6. **ADD**

   (a) 173

   + 205

   (b)

   222

   + 777

   _____

7. **Fill in the gaps**

   1. 527 = _____ hundred _____ tens _____ ones.
   2. _____ = 0 hundreds 9 tens 7 ones.

8. **TAKE AWAY**

1.
```
  72
- 40
----
```
2.
```
  666
- 555
-----
```
3. 34 - 7 = _____
4. A farmer had 30 eggs. He sold 10 eggs. How many eggs remained? _____
5. 24 take away 14 = _____

9. Which one is greater?

$^1/_4$ or $^1/_2$? _____

10.

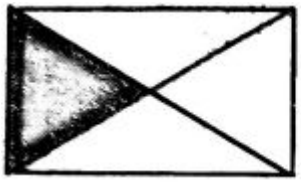

What fraction is shaded?

_____

11. A cow has two horns. How many horns do such 9 cows have?

12.

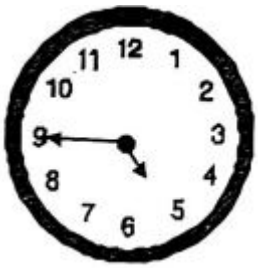

MEASUREMENT

What is the time in the clock face below?

13. A bottle holds 5 litres. Jane used 2 litres. How many litres are left?

14. Kerubo has 30kg of onions. She sold 20kg. She remained with ____ kg.

15. What is the height of our classroom door? _____ (2cm, 2m)

16. Ben bought the following items.

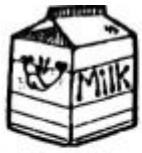

Sh. 55

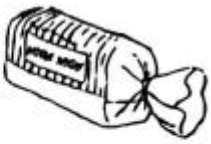

Sh. 65

He paid sh. _____

17. Which one is lighter? Leaf or book. _____

18. **Write ''need or ''want''**

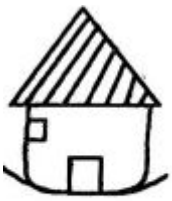

1. _____

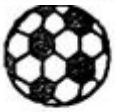

2. _____

19. **GEOMETRY**

Name the lines

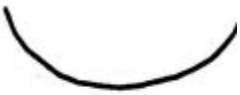

1. _____

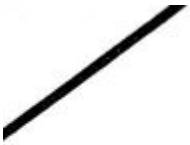

2. _____

20.

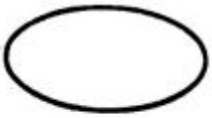

Name the shapes

1. _____

2.

Answers

1.
    1. 81
    2. forty-seven
2.
    1. 100
    2. 15
3. 3
4.
    1. 18
    2. 17
    3. 777
5. 5
6. (a) 378

   (b) 999
7.
    1. 5 - hundred, 2 - tens, 7 - ones
    2. 097
8.
    1. 32
    2. 111
    3. 27
    4. 20
    5. 10
9. $^1/_2$
10. $^1/_4$
11. 18
12. 5:45
13. 3 litres
14. 10 kg
15. 2m
16. Sh. 120
17. leaf
18.
    1. need
    2. want

19. 1. curved
    2. straight
20. 1. oval
    2. rectangle

Get more exam papers on the links below.
Grade 3 Term 1 Opener Exams 2024 Set 1

CBC Grade 3 Term 1 2024 Exams

CBC Grade 3 Exams 2024

All CBC Grade 3 Exams

Thank you
© 2024 EasyElimu Learning Innovations
Call 9am - 5pm: +254703165909, Whatsapp 7am to 11pm: +254700755976 for more