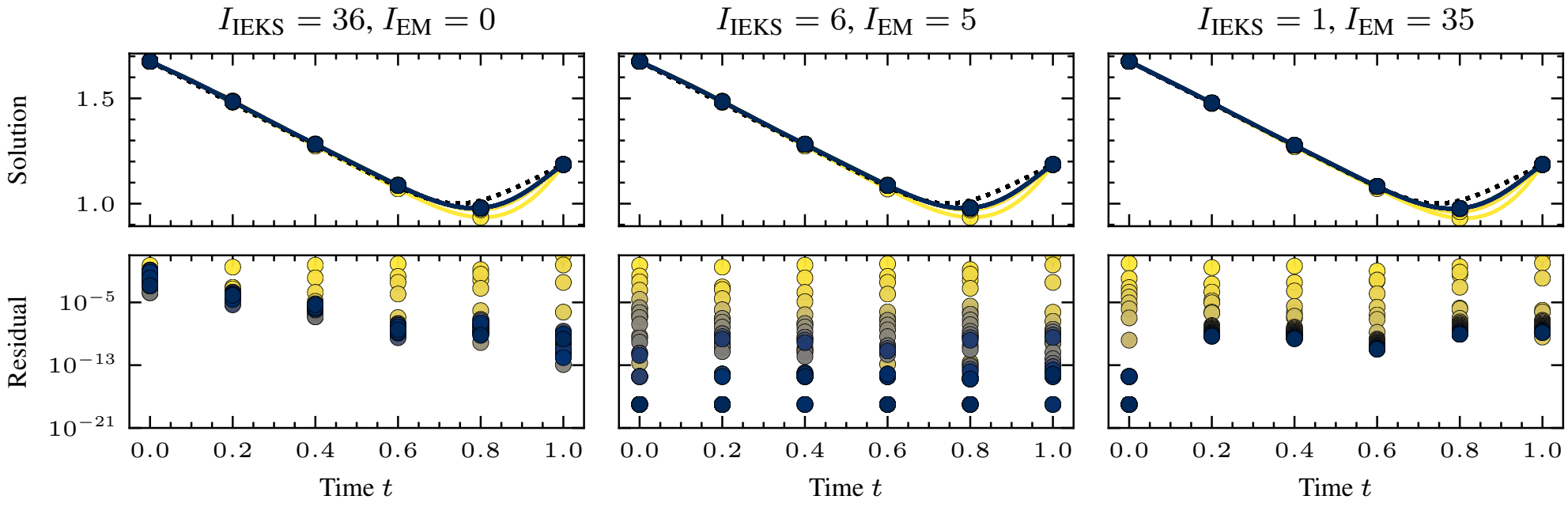
$I_{\mathrm{IEKS}} = 36$, $I_{\mathrm{EM}} = 0$
$I_{\mathrm{IEKS}} = 6$, $I_{\mathrm{EM}} = 5$
$I_{\mathrm{IEKS}} = 1$, $I_{\mathrm{EM}} = 35$
Solution
1.5
1.0
Residual
$10^{-5}$
$10^{-13}$
$10^{-21}$
0.0
0.2
0.4
0.6
0.8
1.0
Time $t$