– Lab1 –
Sliding Windows

1 General Instructions

In this lab you will simulate an existing protocol stack, draw diagrams, and make conclusions. The goal is that you should get an understanding for *sliding windows* protocol. The lab can also be seen as a preparation for the last lab where you (among other things) will implement *sliding windows*.

The lab should be done in a group of two students. A Linux-based tool, simulating the sliding window protocol, is provided for this lab. Both students must be active and be prepared to **motivate** the answers to the lab assistant. **Note that you will not be approved by just showing the simulation results, you should be able to clearly motivate and draw conclusions from your simulation results.**

Read through the entire document **before** you begin with the lab.

Deliverables

- Hand in the lab specification with your answers to the lab assistant (in connection to the oral demonstration).
- Upload a simple text document (just containing your names) to the Blackboard to simplify grading. Note that **each** student should do the upload as grading in the Blackboard is done individually for every student even if the work is done in groups.
- The lab should be completed no later than April 10/12, 2018. After this date the demonstration of Labs 2-3 will be prioritized. Lab 1 can be presented if there are free time-slots in the next lab occasions, or during the next instance of the course.

Name (student 1)	Name (student 2)
User ID (e.g., abc01234)	User ID (e.g., abc01234)

Date

2 Introduction

In this lab you will simulate the sliding window protocol. When performing simulations, you should make notes and later analyze the results to draw conclusions. The goal of the lab is to get a deeper understanding of sliding window protocol and data communication in general.

Depending on the Linux type, i.e., 32-bit or 64-bit, you should run one of the two provided simulation files (mmls32 or mmls64). To check the Linux type go to System Settings -> Details -> OS type.

The simulation tool is self-explanatory. You can set the following parameters for the protocol in the simulation: frame size in bytes, link speed in kbps, number of frames, propagation delay in ms, and window size in number of frames. In order to set the parameters you should use a command in Linux terminal. An example of running the simulation is:

./mmls64 -f 20 -l 100 -n 100 -p 10 -w 16

Which means 20bytes for the frame size, 100kbps for the link speed, 100 frames, 10 ms propagation delay, and 16 frames for the window size.

The result in the terminal is the time to send the whole 100 frames. The result for the above example is:

Frame 100: ACK received at time 196.160 ms from start.

Note: When running the simulator you might get a permission problem by Linux. In this case, you need to change the mode of the runnable file by typing the following command in the Linux terminal: **chmod +x mmls64** or **chmod +x mmls32**

3 Sliding Windows

You should start by measuring the effectiveness for a sliding window. Use the following basic settings: *block size* = 20 bytes, *propagation delay* = 10 ms, *bit speed* = 100 kbps, *error probability* = 0%, and *window size* = 1 (which is the same as a "stop-and-wait" protocol).

Measure the time to send 100 frames from node #0 to node #1 with different window sizes and write down the results in Table 1. The time it takes to send 100 frames is shown in the linux terminal.

Window size Error probability=0%, Bit speed=100kbps, Propagation delay=**10ms**	**Time to send 100 frames (ms)**
1	
2	
4	
8	
16	
32	
64	

Table 1:

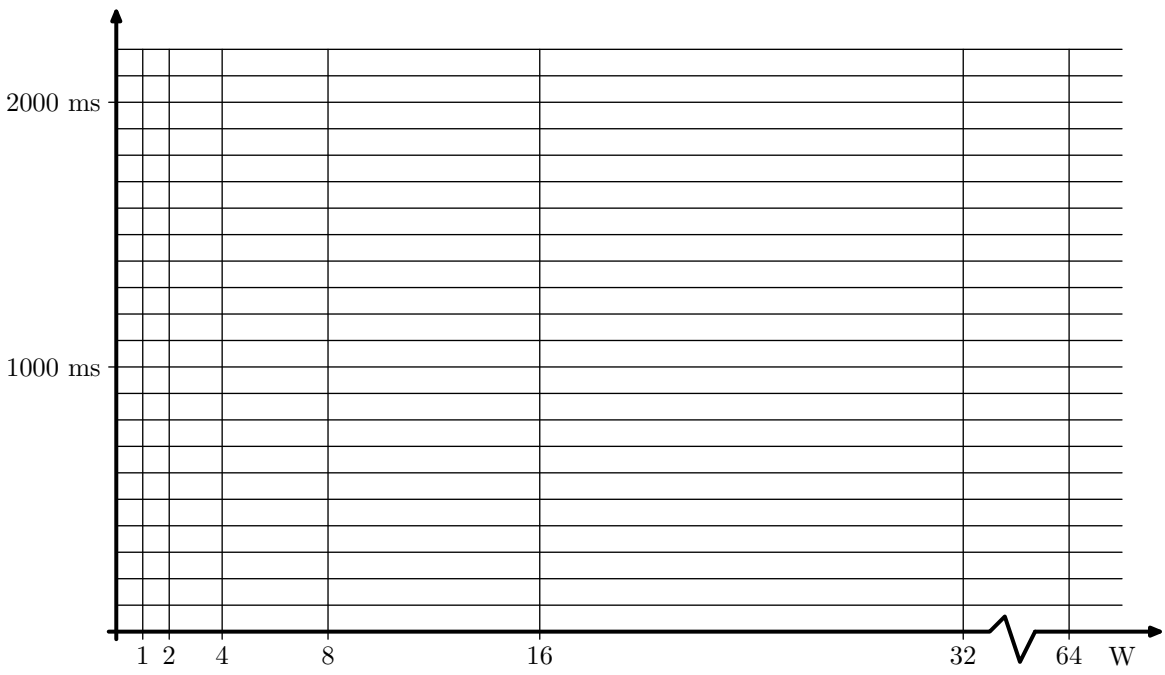

Figure 1: Diagram (Propagation delay=**10ms**)

Next, plot your measured values in the diagram (Figure 1) below.

Also, mark in the diagram in which part that the transfer speed is limited by the window size.

Are the measured values what we could expect?

It is always suitable to make an estimation about the expected result. We start by looking at a "stop-and-wait" protocol, i.e., when W=1. 100 frames, where each consists of 20 bytes, is 2000 bytes data. The bit speed is 100kbps, which means that each frame takes less than 2ms to send. Note that it will take some time to send each packet (from node to medium), e.g. packet creation, queue-transfer, medium-encoding etc. This time (from node to medium) does **not** include the time it takes for a packet to reach its destination through the medium. This delay (from node to node) is known as the *propagation delay* and it depends on the length and speed of the medium (*bit-speed* and *propagation delay* is illustrated in Figure 2 below). However, we can approximate this time (it takes to send each packet) with zero (when comparing to propagation delay T_P). A frame can be sent in $2 * T_P = 20ms$. It should take approximately $100 * 2 * T_P$ to send all frames, which is 2000 ms. This value should (hopefully) be similar to your measured value.

Let us now look at how fast a transfer can be done, i.e., when the window size is so big that maximum speed can be achieved. 2000 bytes takes little less than 200 ms to send if the bit speed is 100kbps. This value should also (hopefully) be similar to the measured value.

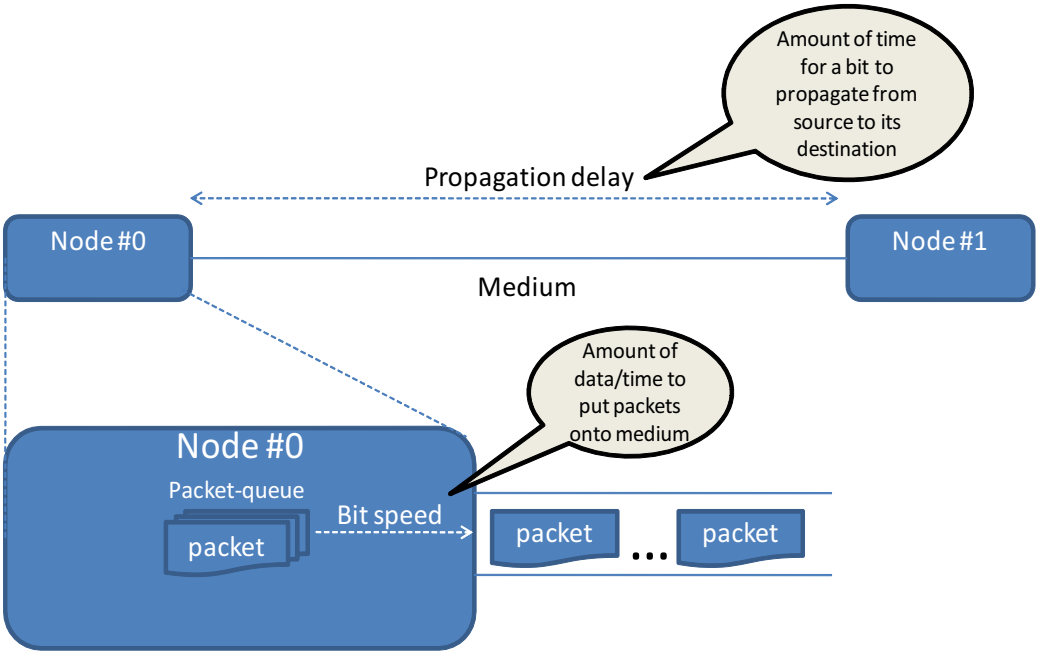

Figure 2: Bit speed and propagation delay

Increase the propagation delay T_P to the double, i.e., 20ms. Redo all measurements with the new setting and write the results in Table 2 below.

Window size Error probability=0%, Bit speed=100kbps, Propagation delay=**20ms**	**Time to send 100 frames (ms)**
1	
2	
4	
8	
16	
32	
64	

Table 2:

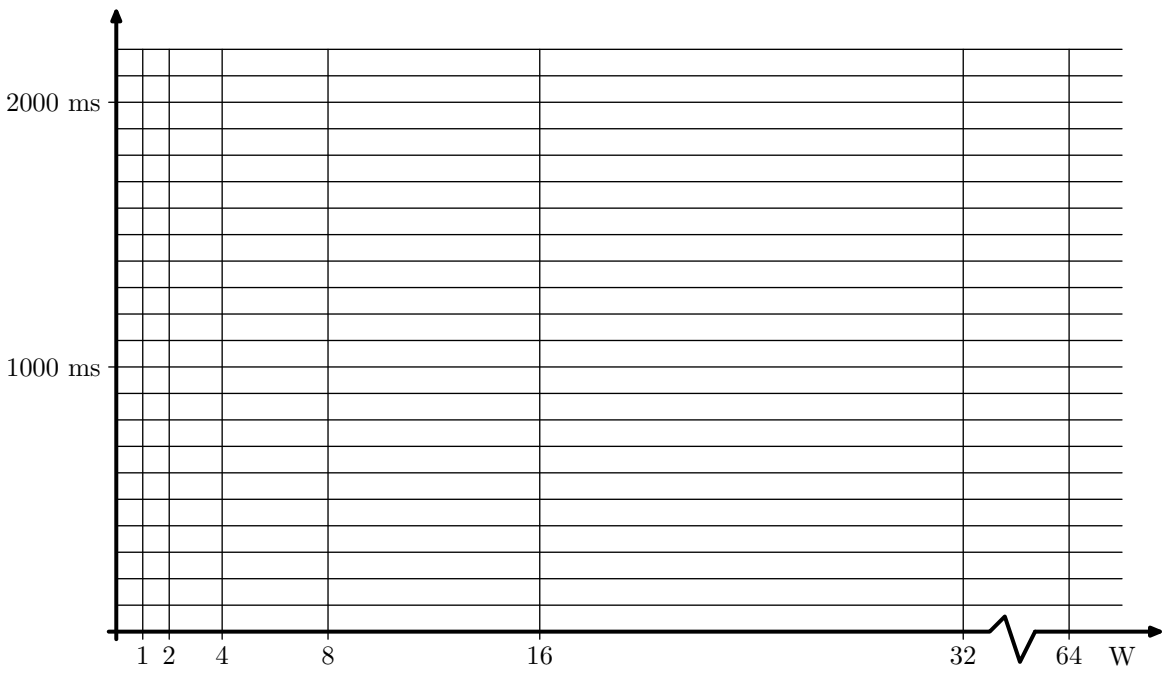

Figure 3: Diagram (Propagation delay=**20ms**)

Before you plot the measured values in the diagram below (Figure 3), try to guess how the diagram should look like, and why!

Start by drawing the curve from the previous measurements (where the propagation delay was 10ms) so that you have something to compare the new curve with. Next, add the new values (where the propagation delay was 20ms).

Explain (in terms of *bit speed*, *propagation delay* and *window size*) the appearance of your plotted curves. Why does the curve suddenly change shape, i.e. why does the transfer time decrease and why does it stabilize suddenly (and not decrease anymore)? Motivate why the curve stabilizes at that particular window size.

Setup the following values: *window size*=16, *bit speed*=100kbps, *propagation delay*=10ms, and *error probability*=0%.

How much can the *propagation delay* be increased before the transfer speed is limited by the window size? It can be difficult to determine the exact point since it a gradually change, but you can use the point where the transfer time has increased by 10%. At some point, the transfer time should increase dramatically, explain why it happens at this point (i.e. at this propagation delay)? The answer should be motivated in terms of *window size*, *bit speed* and *propagation delay*. Please construct a formula showing the connections between the above mentioned parameters.

How much can the *bit speed* be increased before the transfer speed is limited by the window size? Use a fixed propagation delay at 10ms. The total transfer time will off course be decreased when you increase the bit speed, but the transfer time will, at some point, (almost) not be decreased anymore. Why does the transfer time stabilize at this bit speed? The answer should be motivated in terms of *window size*, *bit speed* and *propagation delay*.

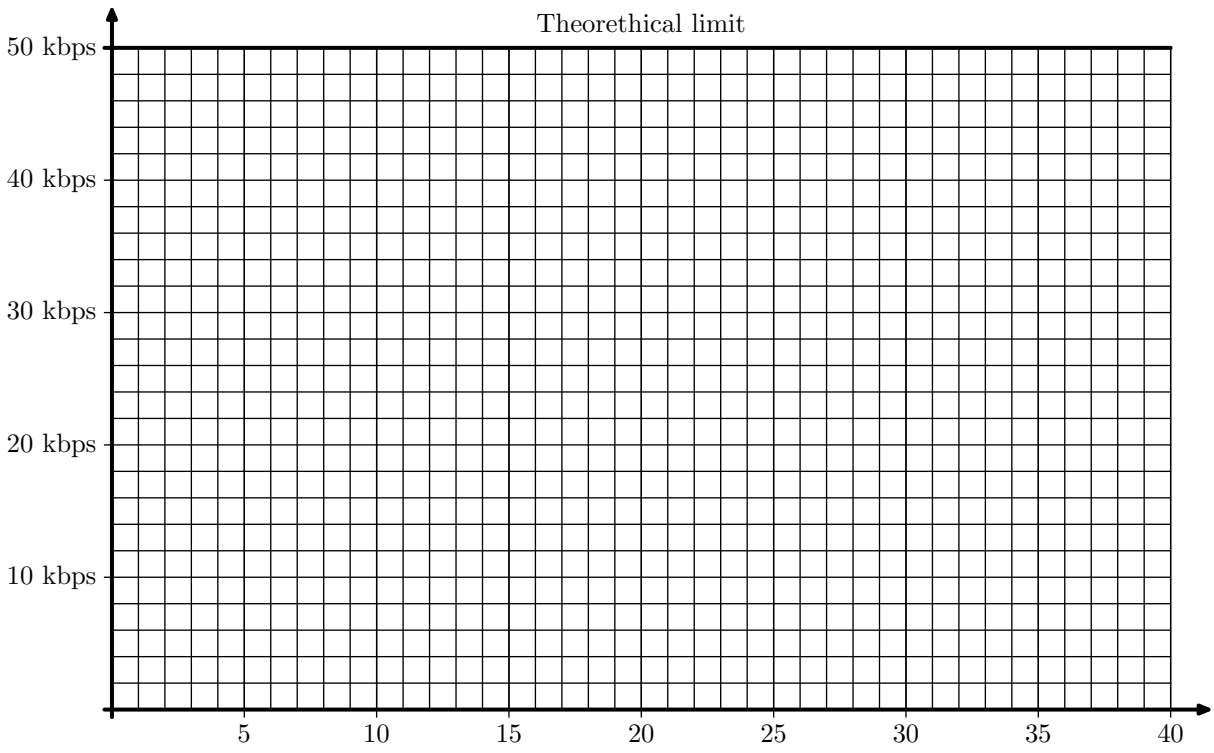

Figure 4: Diagram (Effective transfer speed)

Setup the following values: *window size*=16, *bit speed*=50 kbps, and *error probability*=0%. Measure the time it takes to send 100 frames for different values of T_P (see Table 3 below). Also calculate the measured time in effective transfer speed and plot the values in the diagram (Figure 4).

Propagation delay Error probability=**0%**, Bit speed=50kbps, Window size=16	**Time to send 100 frames** (in milliseconds)	**Effective transfer speed** (2000 bytes data = 16000 bits)
1 ms		
5 ms		
10 ms		
15 ms		
20 ms		
25 ms		
30 ms		
35 ms		
40 ms		

Table 3:

If everything is correct you will clearly see when the window size is insufficient to maintain maximum transfer speed. At approximately which propagation delay does this occur? Motivate your answer in terms of *window size*, *bit speed* and *propagation delay*.