"Subtraction Activity"

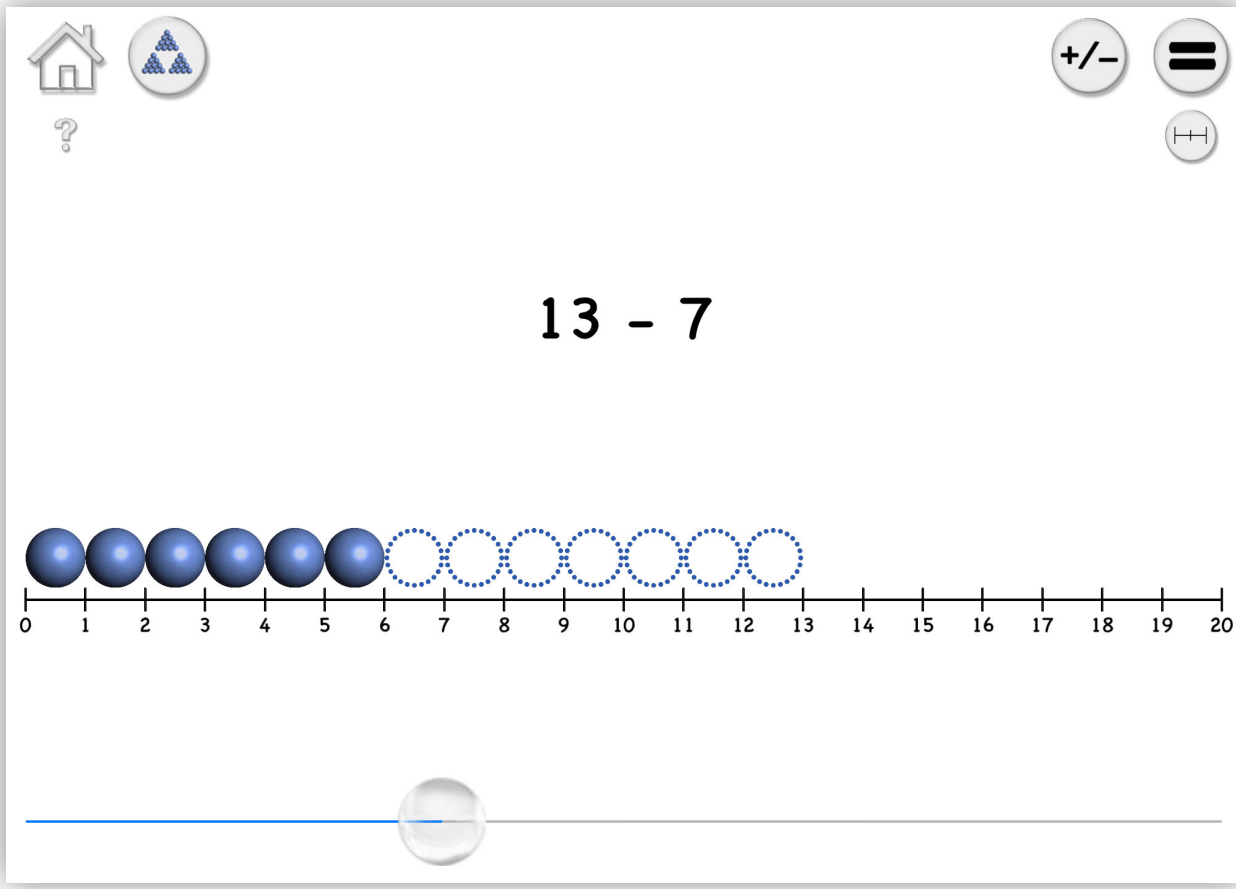

1) Create the number 13 and then press the +/– button.

2) Drag the slider to the left until there are 7 missing.

3) Read the answer using the number line.

4) Press = to check your answer.

Match each equation to a picture and solve by counting the dots

6 - 3 =

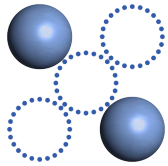

7 - 2 =

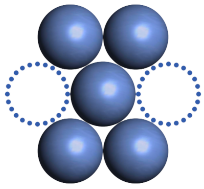

6 - 4 =

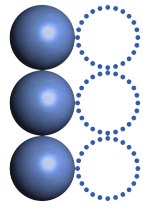

4 - 2 =

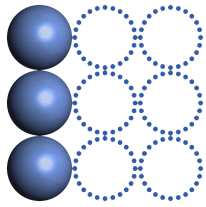

10 - 4 =

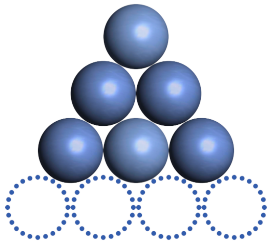

4 - 1 =

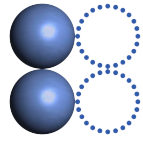

5 - 3 =

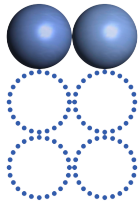

9 - 6 =

Solve the problems by matching each equation picture. One of the equations has no match so check carefully.

6 - 4 =

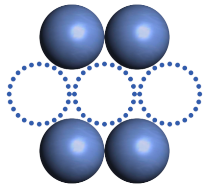

7 - 4 =

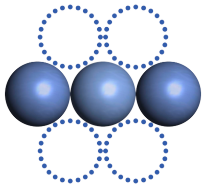

9 - 3 =

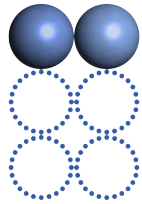

9 - 1 =

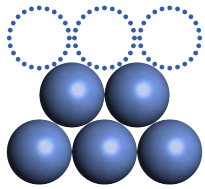

6 - 5 =

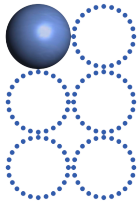

4 - 2 =

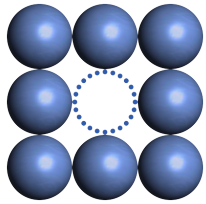

8 - 3 =

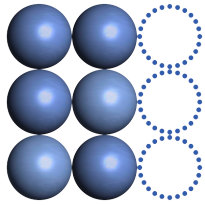

7 - 3 =

Match each equation to a picture and solve by counting the dots

8 - 1 =

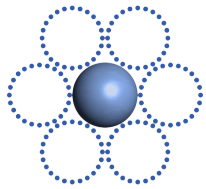

7 - 5 =

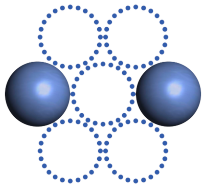

4 - 2 =

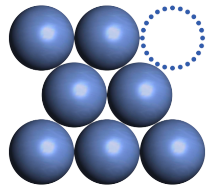

9 - 5 =

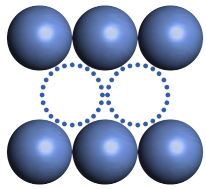

8 - 4 =

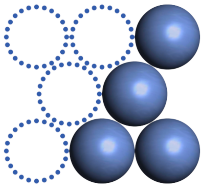

7 - 2 =

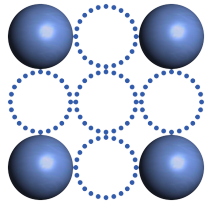

7 - 6 =

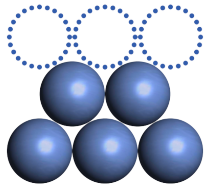

8 - 2 =