Subtracting by Numbers

Subtract and write the correct answer

$$\begin{array}{r} 9 \\ -\ 4 \\ \hline \end{array} \qquad \begin{array}{r} 7 \\ -\ 3 \\ \hline \end{array} \qquad \begin{array}{r} 8 \\ -\ 2 \\ \hline \end{array}$$

$$\begin{array}{r} 10 \\ -\ 5 \\ \hline \end{array} \qquad \begin{array}{r} 7 \\ -\ 5 \\ \hline \end{array} \qquad \begin{array}{r} 5 \\ -\ 3 \\ \hline \end{array}$$

Subtracting by Numbers

Subtract, write and color the correct number

9 - 6 = _____

2 4 3

8 - 2 = _____

6 1 8

10 - 6 = _____

4 7 9

7 - 6 = _____

5 3 1

Subtracting by Numbers

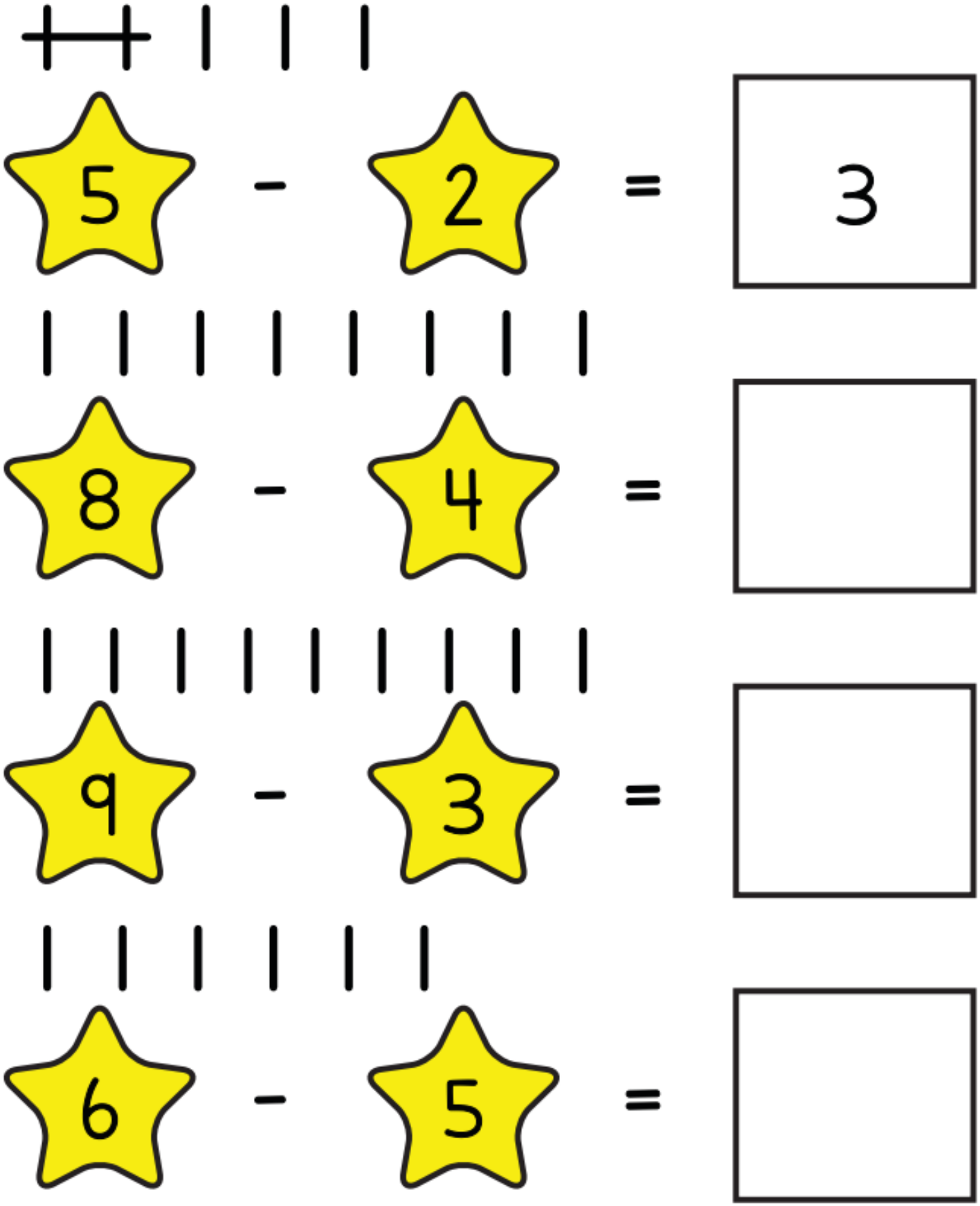

Subtract, cut and write the correct answer, first one is done for you

Subtracting by Numbers

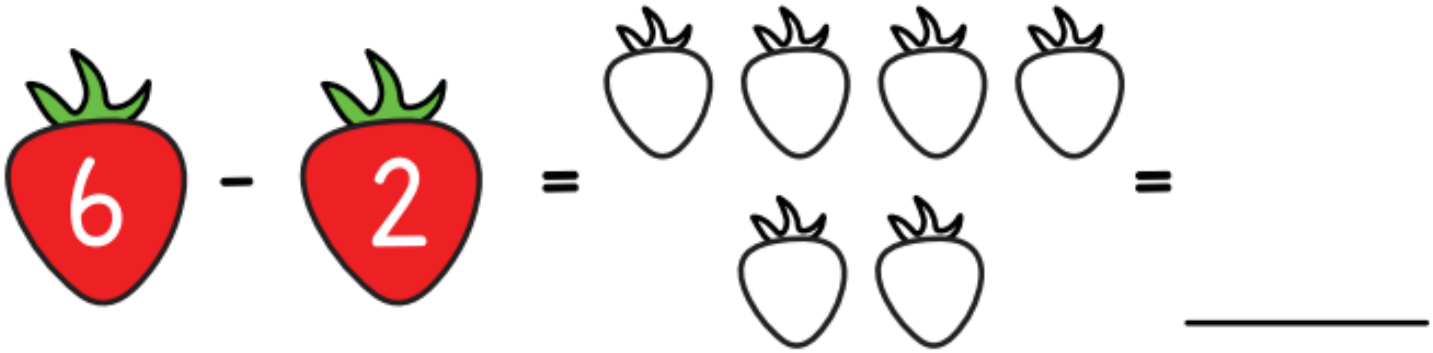

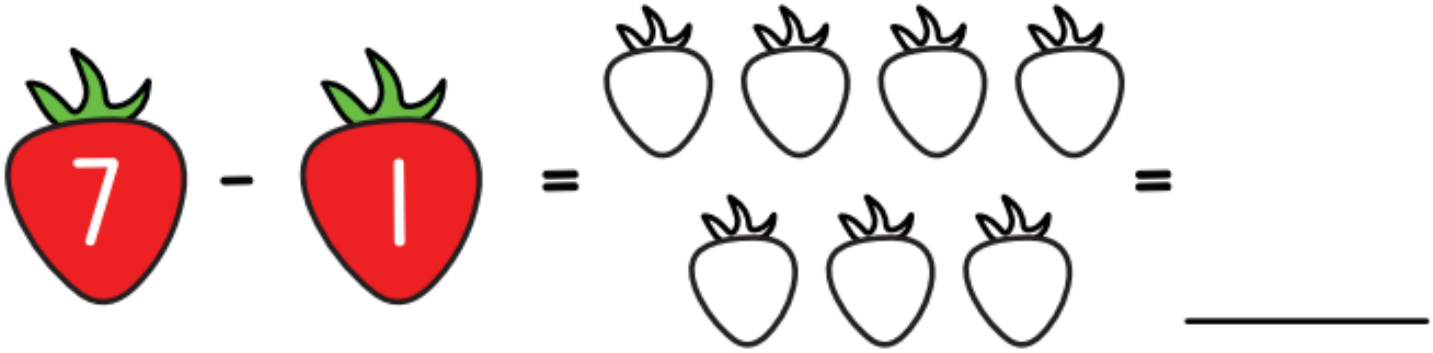

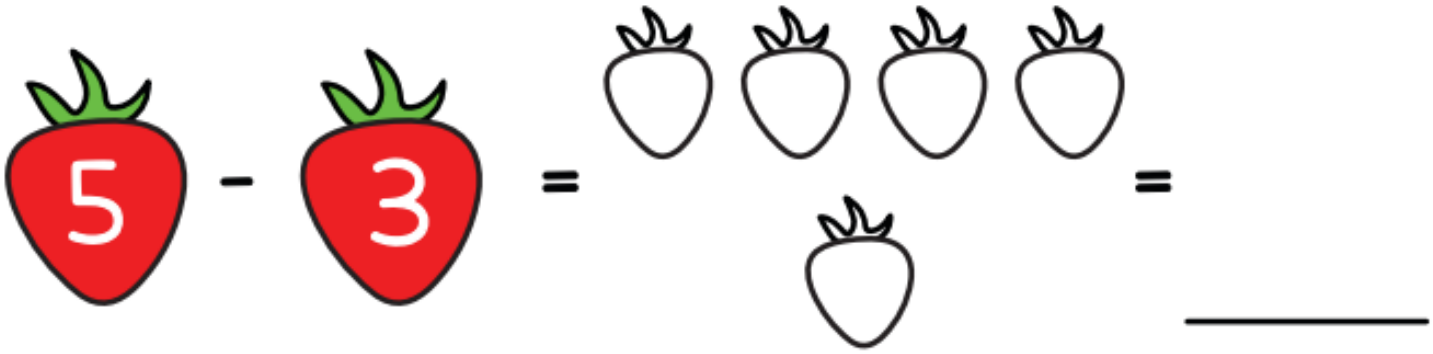

Write and color the strawberry according to the correct answer

Subtracting by Numbers

Write and draw the line to match with the correct answer

6 - 3 = ☐ • • 5

7 - 6 = ☐ • • 4

8 - 3 = ☐ • • 6

9 - 5 = ☐ • • 1

8 - 2 = ☐ • • 3

Subtracting by Pictures and Numbers

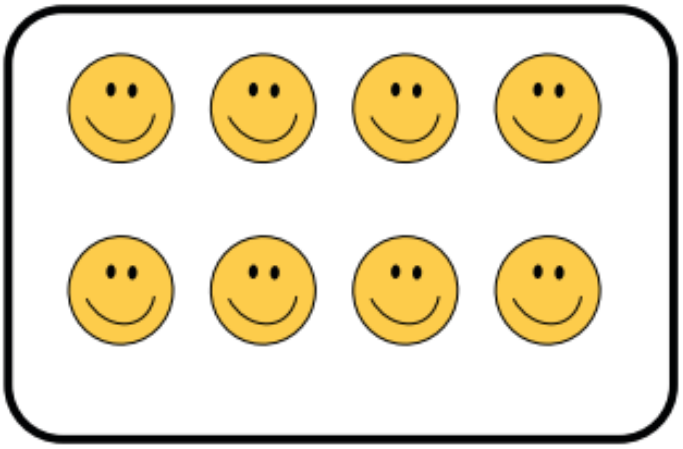

Count the objects, subtract and write the correct answer

8 - 5 =

_____

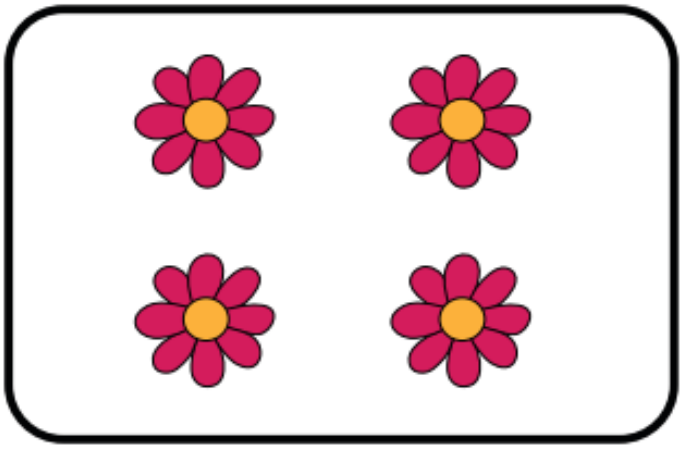

4 - 2 =

_____

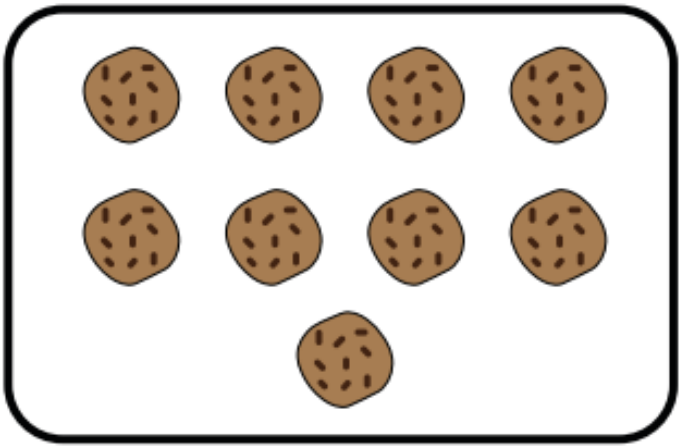

9 - 3 =

_____

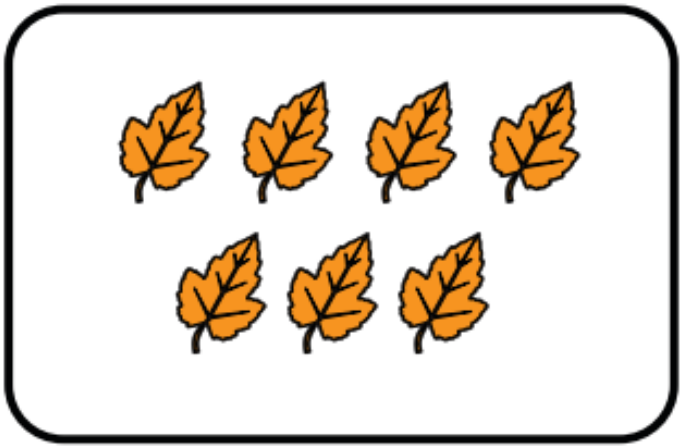

7 - 3 =

_____

Subtracting by Pictures and Numbers

Write the correct number inside the box

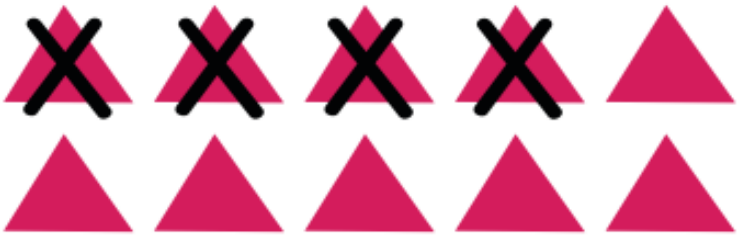

10 - 4 = ☐

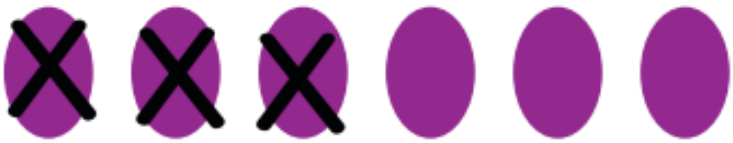

6 - 3 = ☐

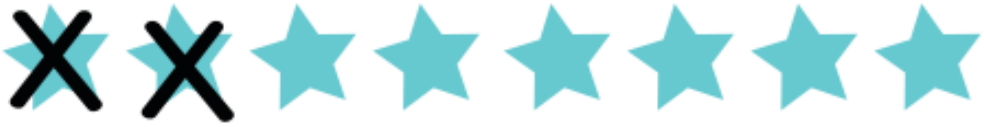

8 - 2 = ☐

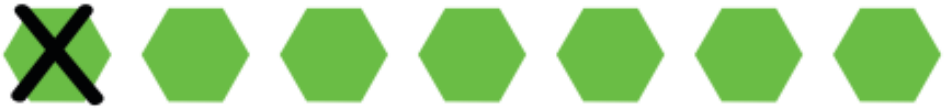

7 - 1 = ☐

Subtracting by Pictures and Numbers

Subtract and write the correct answer inside the box

7 - 1

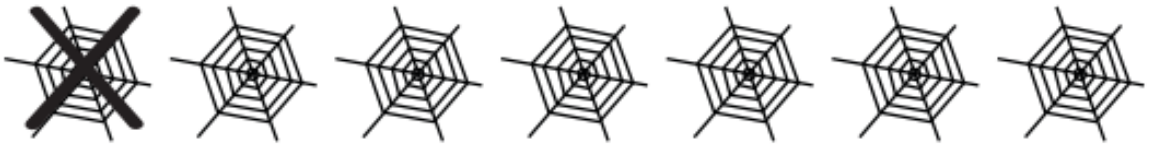

4 - 2

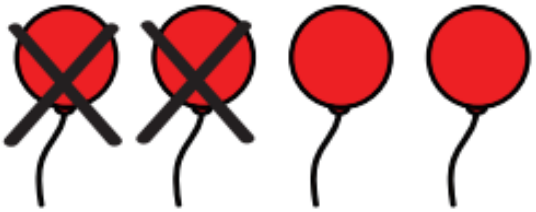

10 - 5

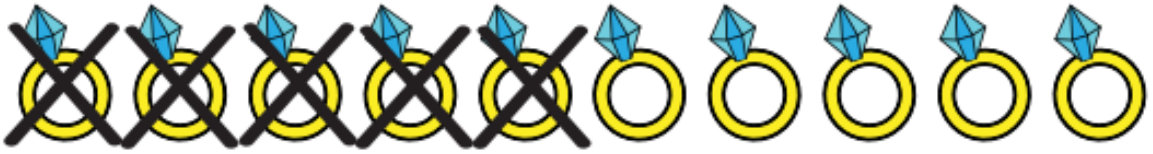

6 - 2

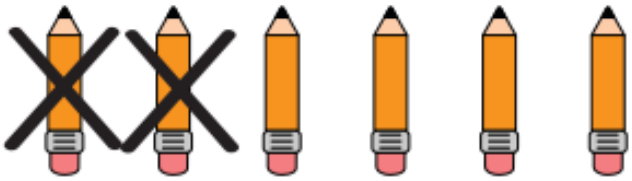

Subtracting by Pictures and Numbers

Subtract and write the correct answer inside the box

5 - 1

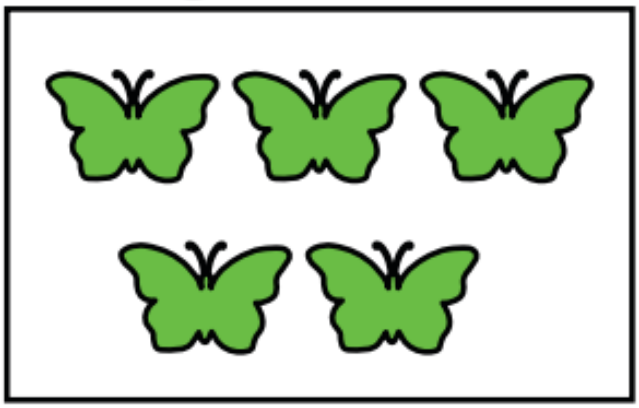

= ☐

7 - 2

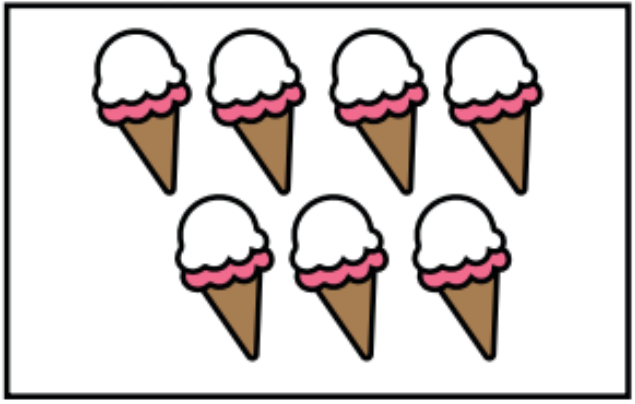

= ☐

5 - 3

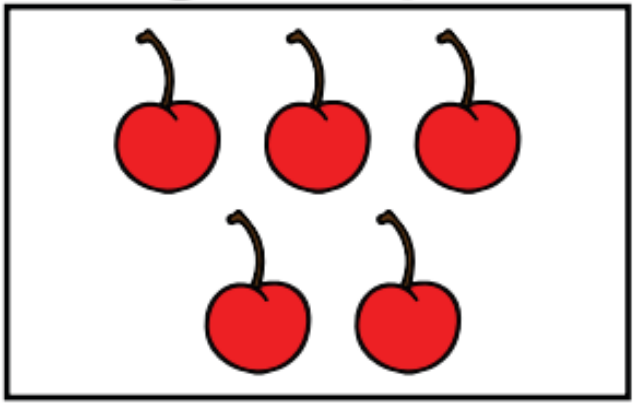

= ☐

Subtracting by Pictures and Numbers

Subtract and write the correct answer

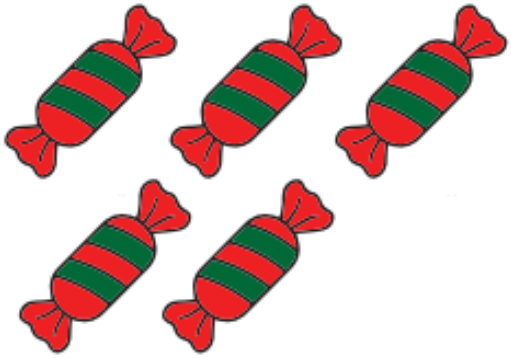

5 - 1 = _____

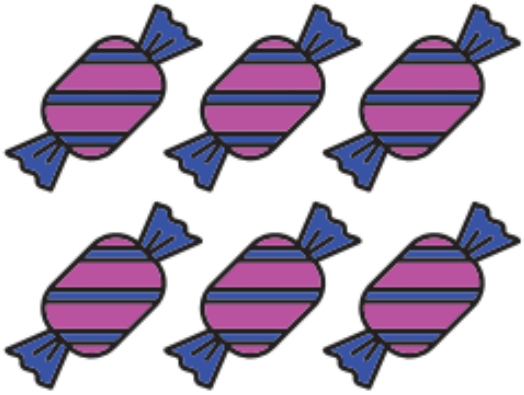

6 - 3 = _____

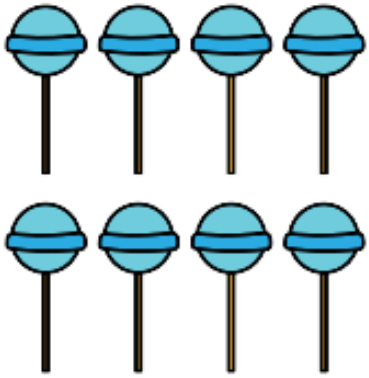

8 - 3 = _____

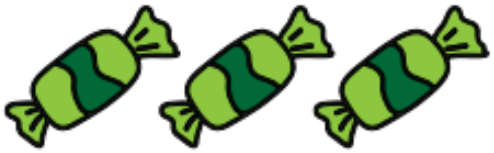

3 - 1 = _____